Student Name: _____

TSSM™
Creating VCE Success

BIOLOGY 2020

Unit 3
Key Topic Test 1 – Plasma Membranes

Recommended writing time*: 45 minutes
Total number of marks available: 45 marks

QUESTION BOOK

* The recommended writing time is a guide to the time students should take to complete this test. Teachers may wish to alter this time and can do so at their own discretion.

© TSSM 2020

Conditions and restrictions

- Students are permitted to bring into the room for this test: pens, pencils, highlighters, erasers, sharpeners and rulers.
- Students are NOT permitted to bring into the room for this test: blank sheets of paper and/or white out liquid/tape.
- No calculator is allowed in this test

Materials supplied

- Question and answer book of 9 pages.

Instructions

- Print your name in the space provided on the top of the front page.
- All written responses must be in English.

Students are NOT permitted to bring mobile phones and/or any other unauthorised electronic communication devices into the room for this test.

© TSSM 2020

SECTION A – Multiple-choice questions

Instructions for Section A

Select the response that is **correct** for the question. A correct answer scores 1; an incorrect answer scores 0. Marks are not deducted for incorrect answers. If more than 1 answer is completed for any question, no mark will be given.

Question 1

The fluid component of the plasma membrane is made up of

A. a lipid bilayer with proteins molecules creating a rigid mosaic

B. a flexible protein bilayer that has cholesterol molecules increasing fluidity

C. a rigid bilayer of phospholipids containing flexible cholesterol molecules

D. a flexible layer of phospholipids which proteins can move through

Question 2

The phospholipid molecule arranges itself into a bilayer because

A. the molecule has two hydrophilic tails

B. the heads are polar and hydrophilic, and the tails are non-polar and hydrophobic

C. water is a polar molecule and like dissolves in like

D. the heads contain lipids and fatty acid tails are phosphate based

Question 3

Sterols in the membrane of plant cells play an important role in decreasing flexibility and permeability of the membrane. In an animal cell the molecule that does this is

A. transport proteins

B. phospholipids

C. cholesterol

D. polar heads and non-polar tails

Question 4

The plasma membrane contains many different forms of proteins that have specific functions based on the three dimensional shape of the protein. Carrier proteins are one form of protein that are responsible for the transport of molecules across the phospholipid bilayer.

Carrier proteins are different from channel proteins in that

A. carrier proteins change shape

B. channel proteins are made from amino acids that are organised into nonpolar holes

C. carrier proteins transport large proteins through endocytosis

D. channel proteins transport large molecules while carrier proteins transport small molecules

© TSSM 2020

Question 5

Membranes are an important cellular semi permeable barrier that allows cells to control the movement of substances into and out of the cell or organelle. This barrier is effective because

A. the membrane has polar and non-polar components that stop the movement of molecules

B. the gaps in the membrane allow oxygen to leak in and out

C. the membrane has recognition proteins that have carbohydrates attached to recognise molecules and facilitate entry

D. hydrophilic heads stop the movement of water-soluble molecules and hydrophobic tails stop the movement of lipids into the cell forming an effective barrier

Question 6

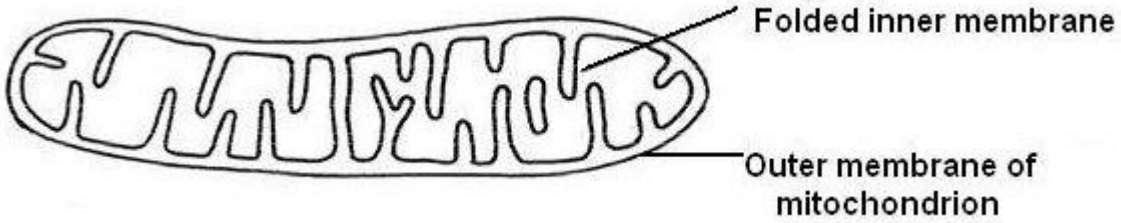

Organelles are surrounded by a membrane in Eukaryotic cells. One such organelle is the mitochondria which is important for ATP production. Molecules important to mitochondrial function need to be moved into and out of the mitochondria. Water, pyruvate (a large molecule produced by the breakdown of glucose in glycolysis), oxygen, and carbon dioxide all need to be moved through the mitochondrial membranes

These molecules move into and out of the mitochondria via

A. carrier molecules only

B. carrier and channel proteins only

C. carrier and channel proteins by diffusion through the phospholipid bilayer

D. osmosis, diffusion and endocytosis

Question 7

If the membranes of the mitochondria were ruptured, the production of ATP would cease. This is because

A. ATP production could not be controlled and would increase until the mitochondria ruptures

B. the molecules required for ATP production could not be transported to the correct place

C. the broken membrane would get in the way of ATP production

D. the broken membrane would no longer have the proteins required for the ETC

© TSSM 2020

Question 8

Ions are essential for the functioning of various processes within cells. An example of this is found in neurons where sodium and potassium ions move across the membrane in so called sodium potassium pumps. These pumps require ATP. This is because

A. sodium and potassium are ions which cannot cross the membrane

B. the ions are being moved against a concentration gradient

C. all carrier proteins require ATP

D. the ions are large molecules that enter via endocytosis which requires ATP

Question 9

Transport of proteins out of a cell requires the following organelles

A. ribosomes, rough endoplasmic reticulum, Golgi

B. rough endoplasmic reticulum, Golgi, mitochondria, vesicles

C. rough endoplasmic reticulum, exocytosis, Golgi, secretory vesicles

D. ribosome, endoplasmic reticulum, Golgi , vacuoles

Question 10

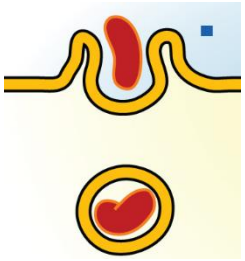

When a white blood cell, such a neutrophil, encounters a bacterial pathogen phagocytosis can occur. Phagocytosis is a form of active transport because

A. vesicle formation requires ATP

B. the cytoskeleton is broken down to form blebs

C. the pathogen is larger than the white blood cell, so energy is needed to move the pathogen to the lymph node

D. the enzymes that break down the pathogen require ATP to work

Question 11

The role of the Golgi is

A. protein synthesis and transport

B. as a modification and packaging system for proteins

C. protein transport and lipid manufacture

D. the site of ribosome production

Question 12

Transport vesicles are different to secretory vesicles as

A. secretory vesicles move proteins to the Golgi for secretion

B. transport vesicles move proteins to the rough endoplasmic reticulum for synthesis

C. transport vesicles move secretory vesicles into position for exocytosis

D. secretory vesicles are released from the Golgi while transport proteins are released from the endoplasmic reticulum

© TSSM 2020

Question 13

Exocytosis is a type of transport that moves substances out of a cell. Exocytosis is required as

A. proteins are too large to move through protein channels

B. bacteria are too large to be moved into a white blood cell any other way

C. large amounts of nutrient need to be imported out of the cell for proper functioning

D. secretory vesicles are too small to be effective transport vessels

Question 14

Some viruses enter a cell by hijacking the cell mediated endocytosis process. They do this by interacting with the receptors on the surface of the membrane and initiating endocytosis causing a vesicle to form around the virus. The organelle that would be involved with this method of entry is the

A. Golgi

B. smooth endoplasmic reticulum

C. secretory vesicle

D. mitochondria

Question 15

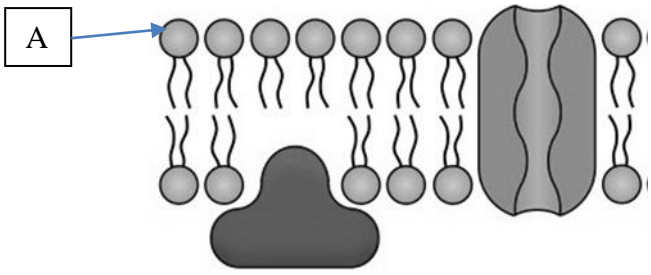

The part of the plasma membrane labelled A in the diagram is

A. a fatty acid

B. hydrophobic

C. lipophobic

D. nonpolar

SECTION B - Short-answer questions

Instructions for Section B

Answer **all** questions in the space provided. Write using a blue or black pen.

Question 1

The definition of osmosis is the movement of water from an area of high concentration to an area of low concentration through a semi permeable membrane.

a. In this context what does semi permeable mean?

_____

_____

2 marks

b. What properties of a membrane allow it to be semi permeable?

_____

_____

2 marks

c. In a saltwater solution water is constantly being lost to the environment due to the higher concentration of salt ions outside of the cell. How do cells move ions into the extracellular environment in this situation?

_____

_____

2 marks

d.

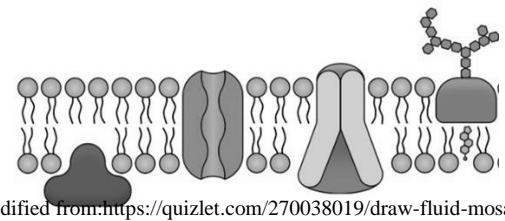

The phospholipid bilayer shown below is described as fluid mosaic model. Name the structure that

Modified from:https://quizlet.com/270038019/draw-fluid-mosaic-model-diagram/

i) Acts to decrease fluidity and permeability

_____

ii) Acts as a recognition molecule

_____

iii) Acts to move glucose into the cell

_____

iv) Acts to move ions down concentration gradient

_____

1 + 1 + 1 + 1 = 4 marks

Total 10 marks

Question 2

The semi permeable membrane controls the movement of molecules based on a variety of factors including size and polarity.

a. Describe how each of the molecules listed cross the semi permeable membrane

Type of Molecule	Example	Method of crossing membrane
Ions		
Large polar		
Small nonpolar		
Small polar		

8 marks

b. Proteins are very large molecules which cannot cross the plasma membrane by the methods described above. Name the process for moving proteins out of a cell and explain why mitochondria are involved in this type of transport

_____

_____

_____

_____

2 marks

c. Engulfment of bacteria by white blood cells involves a specialised form of endocytosis. Name this process.

_____

1 mark

Total 11 marks

© TSSM 2020

Question 3

When transporting a protein through a cell before undergoing exocytosis, there are several different organelles involved.

a. Explain the difference between secretory vesicles and transport vesicles. Name the organelle involved in producing each one to transport proteins

_____

_____

_____

_____

4 marks

b. Name and provide the role for 3 organelles apart from the secretory and transport vesicles involved in protein transport out of a cell.

_____

_____

_____

_____

3 marks

c. Why does a protein need to be transported through a cell within a vesicle?

_____

_____

2 marks

Total 9 marks

END OF KEY TOPIC TEST

© TSSM 2020