T02: Graphs and Transformations

Ex 4C – The graph of $y^2 = x$

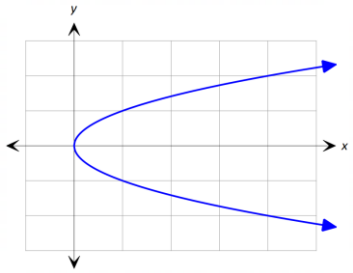

The graph of $y^2 = x$ is a parabola. It can be obtained from the graph of $y = x^2$ by a reflection in the line $y = x$.

The vertex is at $(0,0)$ and the axis of symmetry is the x-axis.

The general equation is given by $(y-k)^2 = a^2(x-h)$, where the value of 'h' and 'k' gives the vertex (h,k) and the axis of symmetry is $y = k$.

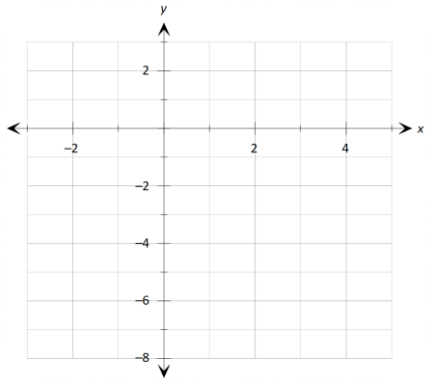

Example: Sketch the graph of $y^2 + 6y - 2x + 5 = 0$.

WS1 – Square-root graph $y = \sqrt{x} = x^{\frac{1}{2}}$

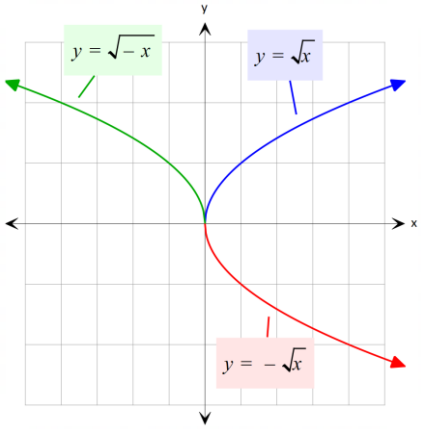

Consider the graphs of $y = \sqrt{x}$, $y = -\sqrt{x}$ and $y = \sqrt{-x}$.

The graph starts at $(0,0)$ and has no asymptotes.

The general equation is given by: $y = a\sqrt{x-h} + k$, where the value of 'h' and 'k' gives the starting point (h,k).

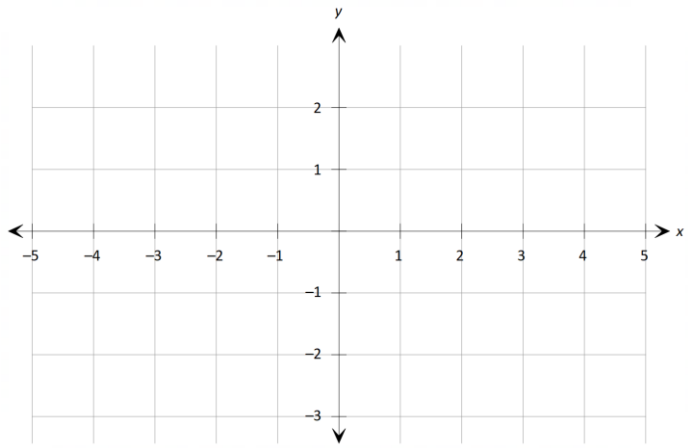

Example: Sketch the graph of $y = -\sqrt{-(x-3)} + 2$. State the domain and range.

Ex 4A / WS3 – Rectangular Hyperbolas

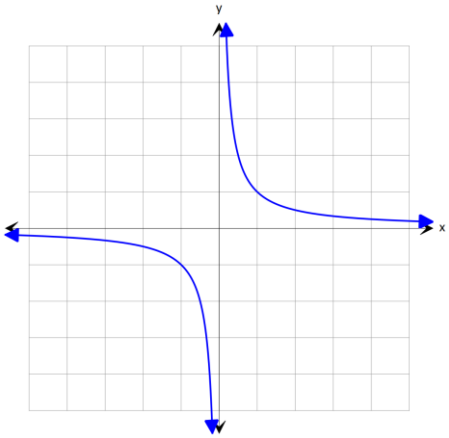

A rectangular hyperbola has the equation: $y = \frac{1}{x}$

The graph goes through the points $(1,1)$ and $(-1,-1)$.

By inspection we can see that the graph approaches the *x* and *y* axes but never quite crosses.

For a rectangular hyperbola, we say: as $x \to +\infty, y \to {}^{+}0$

$x \to -\infty, y \to {}^{-}0$

$x \to {}^{+}0, y \to +\infty$

$x \to {}^{-}0, y \to -\infty$

This is explained by the presence of asymptotes. Asymptotes are straight lines that are never crossed. For $y = \frac{1}{x}$ at $x = 0$, *y* is undefined and vice versa.

The general equation of a rectangular asymptote is given by: $y = \frac{a}{x-h} + k$

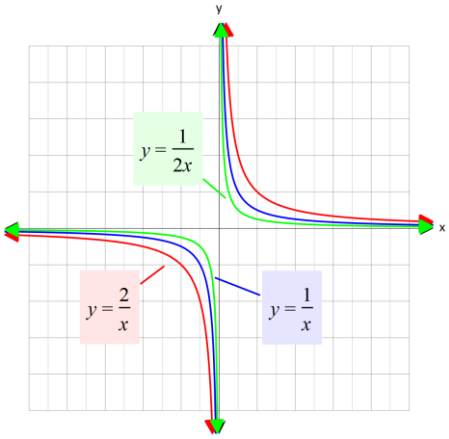

Consider the graphs of $y = \frac{1}{x}$, $y = \frac{2}{x}$ and $y = \frac{1}{2x}$.

Here we are changing the 'dilation' factor of the equation, given the variable '*a*'.

We say the dilated graph has been 'stretched', or dilated from the *x*-axis.

A reflection can also occur in the *x* or the *y* axes.

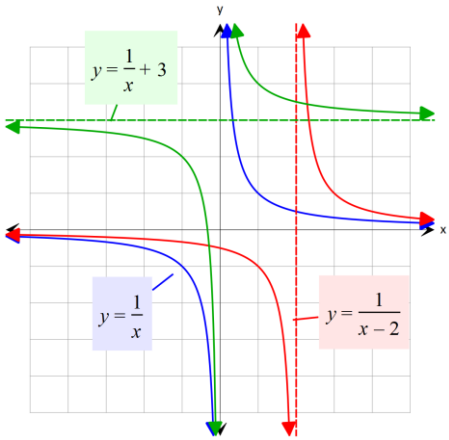

Consider the graphs of $y = \frac{1}{x}$, $y = \frac{1}{x-2}$ and $y = \frac{1}{x} + 3$.

Here we are changing the horizontal and vertical translation, given the variables '*h*' and '*k*' respectively

By changing the value of '*h*' and '*k*', we can change the equation of the vertical and horizontal asymptotes respectively.

Vertical asymptote: $x = h$

Horizontal asymptote: $y = k$

Example: Sketch the graph of $y = -\frac{2}{x+2} - 3$. State the domain and range.

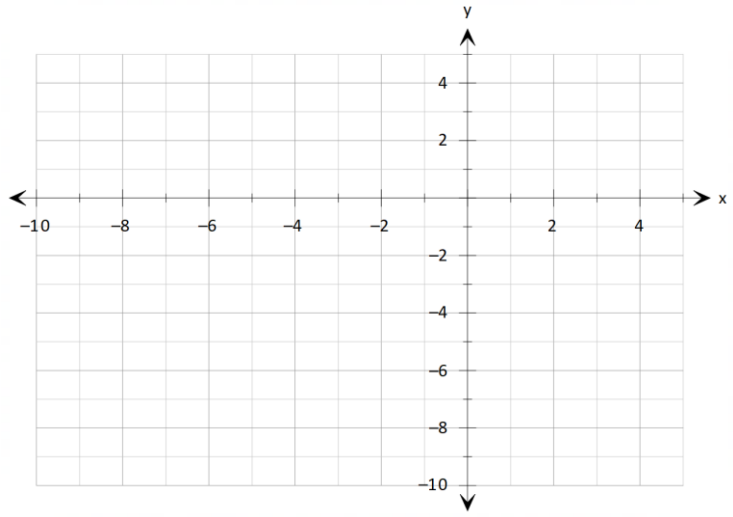

<u>Ex 4B / WS4 – The Truncus</u>

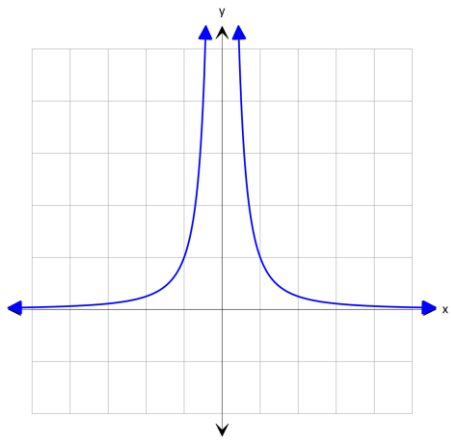

The truncus behaves in a similar fashion to the hyperbola, although has a slightly different shape.

The equation for at truncus is $y = \frac{1}{x^2}$

We write the general equation as: $y = \frac{a}{(x-h)^2} + k$

The asymptotes are given by the equations: $x = h$ and $y = k$

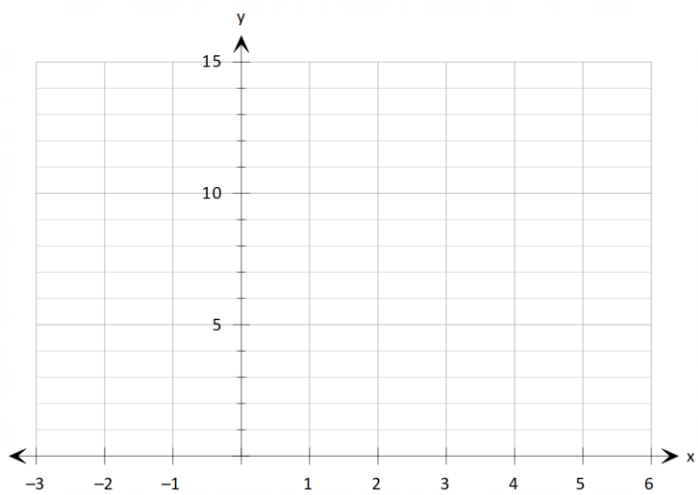

Example: Sketch the graph of $y = \frac{1}{2(x-1)^2} + 4$. State the domain and range.

Ex 4E – Circles

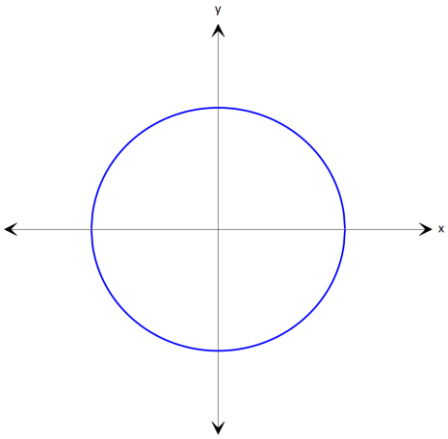

Consider the equation $x^2 + y^2 = 1$

This gives a circle with radius of 1 and origin at $(0,0)$.

We can transform this graph in much the same way as with the other graphs we have looked at so far.

The general equation of a circle is: $(x-h)^2 + (y-k)^2 = r^2$

- '*h*' and '*k*' give the horizontal and vertical translation of the graph respectively, hence, origin of the graph can be found at (h,k).

- '*r*' changes the size of the circle through changing the length of the radius.

Examples:

1.

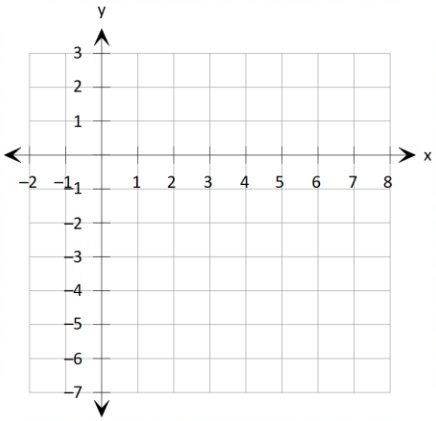

Sketch the graph of $(x-3)^2 + (y+2)^2 = 4^2$

2.

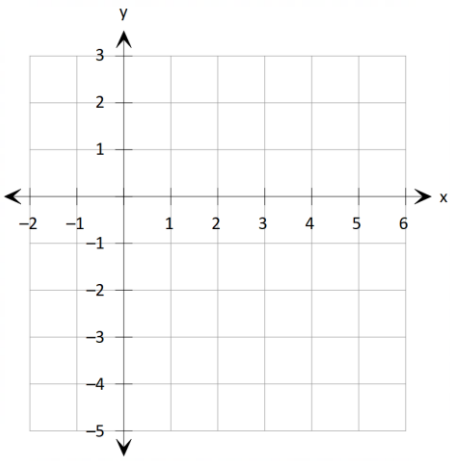

Sketch the graph of $x^2 + y^2 - 4x + 2y = 4$

$$x^2+y^2=r^2$$
$$y^2=r^2-x^2$$
$$y=\pm\sqrt{r^2-x^2}$$

$$(y-k)^2=r^2-(x-h)^2$$
$$y-k=\pm\sqrt{r^2-(x-h)^2}$$
$$y=\pm\sqrt{r^2-(x-h)^2}+k$$

Semi-circles

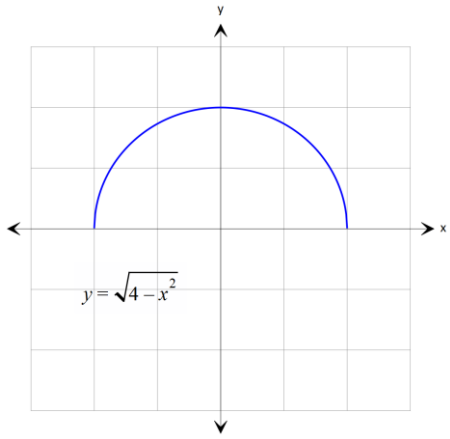

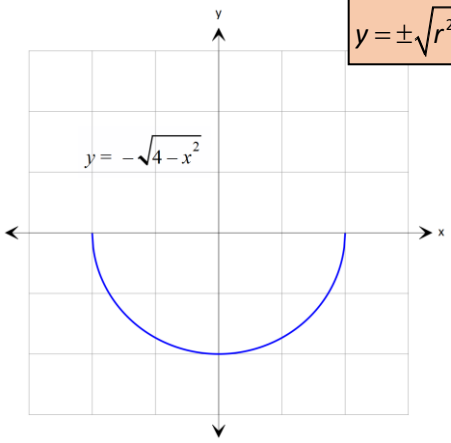

By transposing the equation of a circle we can find the equation of a semi-circle.

$(x-h)^2+(y-k)^2=r^2$

Semi-circles will follow transformations in the same way as circles.

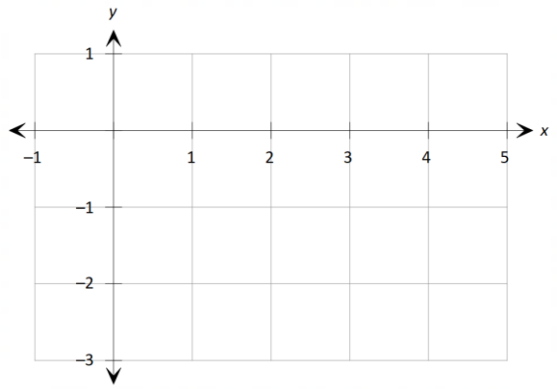

Example: Sketch the graph of $y=-\sqrt{4-(x-2)^2}$

Ex 4F – Determining Rules

Example:

The rectangular hyperbola $y=\frac{a}{x}+k$ passes through the points $(1,8)$ and $(-1,7)$. Find the values of *a* and *k*.

Example:

Find the equation of the circle whose centre is at the point $(-2,3)$ and which passes through the point $(-3,3)$.

<u>Ex 7A/B/C – Combinations of transformations (image notation)</u>

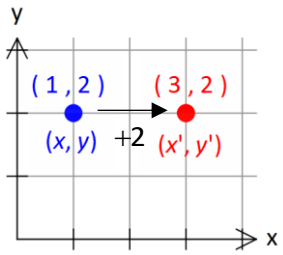

For all transformations it is usual to let the original point be denoted by (x,y) and the *image* (after translation) by (x',y').

A translation of *h* units in the positive *x* direction and *k* units in the positive *y* direction will translate the point $(x,\ y)$ to $(x+h,\ y+k)$.

The image will therefore have the points:

$x'=x+h$ $\qquad\qquad$ $y'=y+k$

For graph with rule $y=f(x)$, we can find the rule for the translated graph by solving for *x* and *y* and substituting into the rule.

$x=x'-h$ $\qquad\qquad$ $y=y'-k$

In general for the equation: $\quad y=f(x)$

The translated function will be: $y'-k=f(x'-h)$ or $y'=f(x'-h)+k$

Example:

For the graph of $y=\dfrac{1}{x}$, write the new rule if it undergoes a translation of 2 units in the positive x-direction and 3 units in the negative y-direction.

Dilations and reflections on graphs can be determined in much the same way as translations.

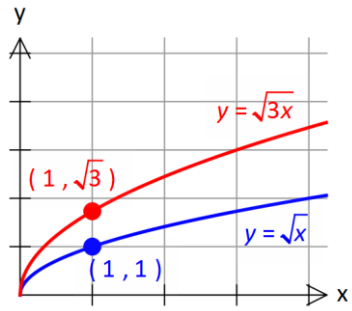

A dilation *from* the *x*-axis of factor *a* affects the *y*-values.

$(x,\ y) \rightarrow (x,\ ay)$

$\therefore y = a \times f(x)$

A dilation *from* the *y*-axis of factor *b* affects the *x*-values.

$(x,\ y) \rightarrow (bx, y)$

$\therefore y = f\left(\frac{x}{b}\right)$

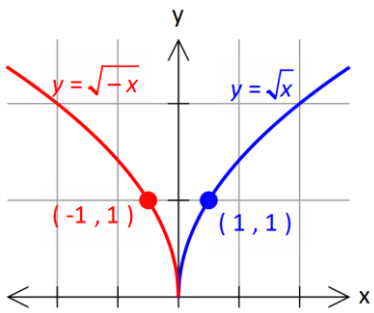

A reflection in the *x*-axis affects the *y*-values.

$(x,\ y) \rightarrow (x,\ -y)$

$\therefore y = -f(x)$

A reflection in the *y*-axis affects the *x*-values.

$(x,\ y) \rightarrow (-x,\ y)$

$\therefore y = f(-x)$

Example: Write down the rule obtained when $y = \frac{1}{x}$ is:

a) Dilated by a factor of 2 from the *x* axis

b) Reflected about the *y*-axis, following by a translation of 4 units in the negative x-direction.

<u>Ex 7D – Determining Transformations</u>

To determine transformations, we can do mapping in reverse.

Example: Find the sequence of transformations which takes the graph of $y=\sqrt{x}$ to $y=-\sqrt{x-3}+1$

Example: Find the sequence of transformation which takes the graph of $y=(5x-1)^2+6$ to the graph of $y=x^2$.

<u>Ex 7E – Transformations of graphs of functions</u>

Example:
A transformation is defined by the rule $(x,y)\to(-2y-1,3x+1)$. Find the image of the straight line with equation $y=3x-4$ under this transformation.

reflection in the line $y=x$

Example:
Find a sequence of transformations that takes the graph of the quadratic function with rule $f_1(x)=x^2+4x+12$ to the graph of the quadratic function with rule $f_2(x)=3x^2+6x+5$.

transformations of quadratics