GRAEME LOFTS | MERRIN J. EVERGREEN

JACARANDA SCIENCE QUEST 10

VICTORIAN CURRICULUM | SECOND EDITION

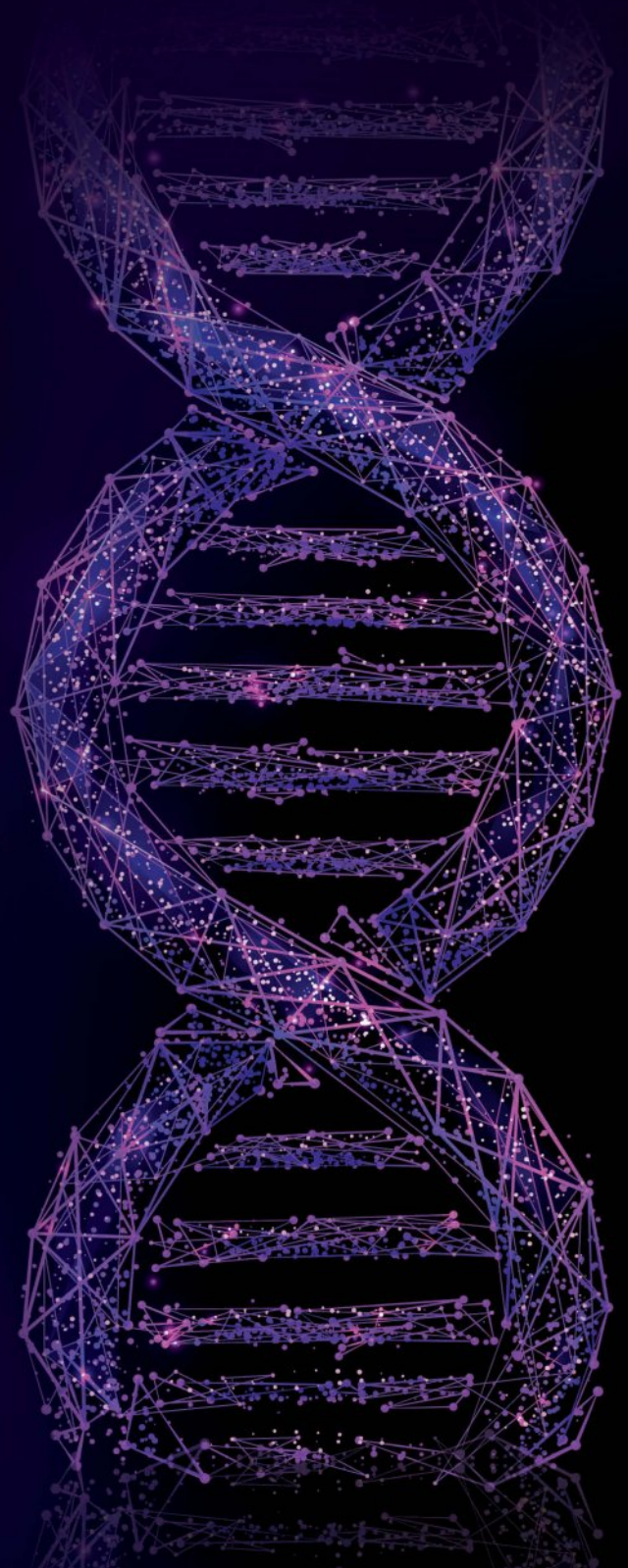

learn on
www.jacplus.com.au

jacaranda
A Wiley Brand

JACARANDA

SCIENCE QUEST 10

VICTORIAN CURRICULUM | SECOND EDITION

JACARANDA SCIENCE QUEST 10

VICTORIAN CURRICULUM | SECOND EDITION

GRAEME LOFTS | MERRIN J. EVERGREEN

CONTRIBUTING AUTHORS

Catherine Bellair | Charlotte Lee | John E. Morley

Frances Na | Neale Taylor | Ben Williams

jacaranda

A Wiley Brand

Second edition published 2021 by
John Wiley & Sons Australia, Ltd
42 McDougall Street, Milton, Qld 4064

First edition published 2015
First revised edition published 2018

Typeset in 11/14 pt TimesLTStd

© Clynton Educational Services and Evergreen Quest Pty Ltd 2015, 2018, 2021

The moral rights of the authors have been asserted.

ISBN: 978-0-7303-8688-9

Reproduction and communication for educational purposes
The Australian *Copyright Act 1968* (the Act) allows a maximum of one chapter or 10% of the pages of this work, whichever is the greater, to be reproduced and/or communicated by any educational institution for its educational purposes provided that the educational institution (or the body that administers it) has given a remuneration notice to Copyright Agency Limited (CAL).

Reproduction and communication for other purposes
Except as permitted under the Act (for example, a fair dealing for the purposes of study, research, criticism or review), no part of this book may be reproduced, stored in a retrieval system, communicated or transmitted in any form or by any means without prior written permission. All inquiries should be made to the publisher.

Trademarks
Jacaranda, the JacPLUS logo, the learnON, assessON and studyON logos, Wiley and the Wiley logo, and any related trade dress are trademarks or registered trademarks of John Wiley & Sons Inc. and/or its affiliates in the United States, Australia and in other countries, and may not be used without written permission. All other trademarks are the property of their respective owners.

Front cover images: © anttoniart/Shutterstock

Illustrated by various artists, diacriTech and Wiley Composition Services

Typeset in India by diacriTech

NATIONAL LIBRARY OF AUSTRALIA

A catalogue record for this book is available from the National Library of Australia

All activities have been written with the safety of both teacher and student in mind. Some, however, involve physical activity or the use of equipment or tools. All due care should be taken when performing such activities. Neither the publisher nor the authors can accept responsibility for any injury that may be sustained when completing activities described in this textbook.

This suite of print and digital resources may contain images of, or references to, members of Aboriginal and Torres Strait Islander communities who are, or may be, deceased. These images and references have been included to help Australian students from all cultural backgrounds develop a better understanding of Aboriginal and Torres Strait Islander peoples' history, culture and lived experience.

CONTENTS

Preface vii
About the authors viii
About this title x
Access all of your online resources xii
Acknowledgments xv

SCIENCE INQUIRY

1 Investigating science 1

1.1 Overview 2
1.2 Thinking flexibly 4
1.3 Science and ethics 13
1.4 Designing and conducting your own investigation 23
1.5 **SkillBuilder** — Controlled, dependent and independent variables ..... online only
1.6 **SkillBuilder** — Writing an aim and forming a hypothesis ..... online only
1.7 **SkillBuilder** — Measuring and reading scales ..... online only
1.8 **SkillBuilder** — Creating a simple column or bar graph ..... online only
1.9 **SkillBuilder** — Drawing a line graph ..... online only
1.10 Sample scientific investigation 39
1.11 Using secondary sources to draw conclusions 42
1.12 Using spreadsheets 45
1.13 **SkillBuilder** — Using a spreadsheet ..... online only
1.14 Using data loggers and databases 51
1.15 Review 55

BIOLOGICAL SCIENCES

2 Getting into genes 63

2.1 Overview 64
2.2 Chromosomes, genes and DNA 67
2.3 Discovering the structure of DNA 77
2.4 Unlocking the DNA code 83
2.5 Changing the code through mutations 94
2.6 Exploring patterns in the genome and genetic sequences 101
2.7 Dividing to multiply through cell division 110
2.8 Passing on genes to the next generation 121
2.9 Punnett squares and predicting inheritance 130
2.10 Interpreting pedigree charts 139
2.11 Exposing your genes through genetic testing 146
2.12 Biotechnological tools to edit the genome 155
2.13 Interwoven stories of DNA and the genome 163
2.14 Thinking tools — Priority grids 171
2.15 Project — The gene lab 173
2.16 Review 174

3 Evolution 187

3.1 Overview 188
3.2 Classification 192
3.3 Biodiversity and variation 196
3.4 The evolution revolution 206
3.5 Natural selection 213
3.6 Evolution and speciation 221
3.7 Geological time and biogeography 229
3.8 Yesterday's plants 236
3.9 Fossils 239
3.10 More evidence for evolution 249
3.11 Origin of whose species? 256
3.12 Exploring extinction 262
3.13 Tapestries within our biosphere 269
3.14 Thinking tools — Gantt charts 275
3.15 Project — Natural selection board game 277
3.16 Review 278

CHEMICAL SCIENCES

4 Chemical patterns 289

4.1 Overview 290
4.2 The periodic table 293
4.3 Electrons, electron configuration and shells 307
4.4 Ionic bonding — Give and take 314
4.5 Covalent bonding — When sharing works best 321
4.6 The reactivity of metals 326
4.7 Finding the right formula 333
4.8 Thinking tools — Concept maps and mind maps 342
4.9 Project — The mystery metal 345
4.10 Review 346

5 Chemical reactions 353

5.1 Overview 354
5.2 Chemical formulae and equations 356
5.3 Precipitation reactions 360
5.4 Dangerous goods and hazardous substances 366
5.5 Types of chemical reactions 372

5.6 Batteries and electrolysis 379
5.7 Producing salts 382
5.8 Fuels and hydrocarbons 386
5.9 Polymers 392
5.10 Rates of reaction 397
5.11 Thinking tools — Target maps 402
5.12 Project — Flavour fountain 404
5.13 Review 405

EARTH AND SPACE SCIENCES

6 The mysterious universe 413

6.1 Overview 414
6.2 Observing the night sky 416
6.3 Stars — A life story 421
6.4 The changing universe 429
6.5 How it all began 433
6.6 Eyes on the universe 439
6.7 Thinking tools — Matrixes 445
6.8 Review 446

7 Global systems 451

7.1 Overview 452
7.2 Global systems 454
7.3 Climate patterns 468
7.4 Climate change 475
7.5 Biodiversity and climate change 488
7.6 Cool solutions 498
7.7 Thinking tools — Fishbone diagrams 509
7.8 Project — Fifty years later 511
7.9 Review 512

PHYSICAL SCIENCES

8 Forces, energy and motion 519

8.1 Overview 520
8.2 Average speed, distance and time 522
8.3 Measuring speed 530
8.4 Acceleration and changes in velocity 536
8.5 Forces and Newton's First Law of Motion 541
8.6 Newton's Second Law of Motion 549
8.7 Newton's Third Law of Motion 552
8.8 Work and energy 556
8.9 Conservation of energy 561
8.10 Designing safety devices 567
8.11 Thinking tools — Cycle maps 572
8.12 Project — Rock and roller-coaster 574
8.13 Review 575

ELECTIVE TOPICS

online only

9 Science quests 585

9.1 Overview
9.2 Endless possibilities
9.3 From superheroes to super science
9.4 The nanoworld
9.5 Stem cells
9.6 Moving to Mars
9.7 The science quest continues
9.8 Review

online only

10 Psychology 587

10.1 Overview
10.2 Introducing psychology
10.3 The brain
10.4 Intelligence
10.5 Emotions and communication
10.6 Sleep and sleep disorders
10.7 Psychopathology
10.8 Treatment of mental disorders
10.9 Groups and social psychology
10.10 Forensic psychology
10.11 Review

online only

11 Forensics 589

11.1 Overview
11.2 *The Forensic Herald*
11.3 Who knows who dunnit?
11.4 Forensic toolbox
11.5 Discovering the truth through forensics
11.6 Clues from blood
11.7 Clues in hair, fibres and tracks
11.8 Life as a forensic scientist
11.9 Forensics and the future
11.10 Review

Glossary 591
Periodic table 604
Index 606

PREFACE

To the science student

Science is both a body of knowledge and a way of learning. It helps you to understand the world around you: why the sun rises and sets every day, why it rains, how you see and hear, why you need a skeleton and how to treat water to make it safe to drink. You can't escape the benefits of science. Whenever you turn on a light, eat food, watch television or flush the toilet, you are using the products of scientific knowledge and inquiry.

Global warming, pandemics, overpopulation, food and resource shortages, pollution and the consequences of the use of nuclear weapons are examples of issues that currently challenge our world. Possible solutions to some of these challenges may be found by applying our scientific knowledge to develop new technologies and creative ways of rethinking the problems. It's not just scientists who solve these problems; people with an understanding of science, like you, can influence the future. It can be as simple as using a recycling bin or saving energy or water in your home.

Scientific inquiry is a method of learning. It can involve, for example, investigating whether life is possible on other planets, discovering how to make plants grow faster, finding out how to swim faster and even finding a cure for cancer. You are living in a period in which knowledge is growing faster than ever before and technology is changing at an incredible rate.

Learning how to learn is becoming just as important as learning itself. *Science Quest* has been designed to help you learn how to learn, enable you to 'put on the shoes of a scientist' and take you on a quest for scientific knowledge and understanding.

To the science teacher

This edition of the *Science Quest* series has been developed in response to the Australian curriculum for Science. The Victorian Curriculum focuses on seven **General capabilities** (literacy, numeracy, ICT competence, critical and creative thinking, ethical behaviour, personal and social competence, and intercultural understanding). The history and culture of Aboriginal and Torres Strait Islanders, Australia's engagement with Asia, and sustainability have been embedded with the general capabilities where relevant and appropriate.

Science Quest interweaves **Science understanding** with **Science as a human endeavour** and **Science inquiry skills** under the umbrella of six **Overarching ideas** that 'represent key aspects of a scientific view of the world and bridge knowledge and understanding across the disciplines of science'.

The Victorian Science curriculum provides the basis for the development of a Science curriculum in schools throughout Victoria. However, it does not specify what you do in your classroom and how to engage individual classes and students.

We have attempted to make the *Science Quest* VC series a valuable asset for teachers, and interesting and relevant to the students who are using it. *Science Quest* comes complete with online support for students, including answers to questions, interactivities to help students investigate concepts, and video eLessons featuring real scientists and real-world science.

Exclusively for teachers, the online *Science Quest* teacher resources provide teaching advice and suggested additional resources, testmaker questions with assessment rubrics, and worksheets and answers.

Graeme Lofts and *Merrin J. Evergreen*

ABOUT THE AUTHORS

AUTHORS

Dr Merrin J. Evergreen

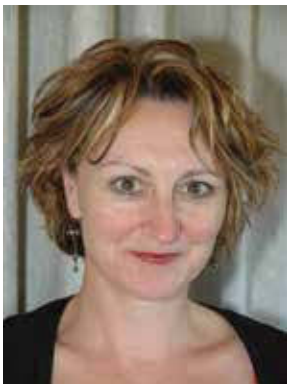

Merrin J. Evergreen has been awarded academic qualifications from five different Australian universities, and was awarded Monash University's Jeff Northfield Memorial Award for Excellence in Teacher Research.

Merrin loves the excitement and fun of learning, and with thirty years of experience as a science and biology teacher (both Victorian Certificate of Education and International Baccalaureate), Merrin endeavours to share and transfer both her passion and understanding of teaching and learning into each new and evolving edition. Her quest continues to be that of inspiring others with the excitement of learning and understanding more about ourselves, our world, and our place within it.

Graeme Lofts

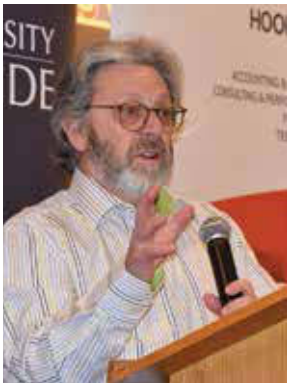

Graeme Lofts has taught physics, science and mathematics at both government and independent schools in Victoria for more than twenty-three years. He has also lectured in Science Education at the University of Melbourne and RMIT University. During his teaching career Graeme was awarded an International Teaching Fellowship, the BHP Science Teacher Award and an STAV Fellowship 'for major contributions to the Science Teachers' Association of Victoria'.

Graeme remains passionate about science education and is keen to see *Science Quest* continue to improve and adapt to rapidly advancing teaching and learning technology. He is determined that it must remain relevant and address important issues of concern for the students and teachers using it.

CONTRIBUTING AUTHORS

Catherine Bellair

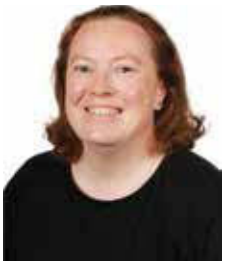

Catherine Bellair has a Bachelor of Science (Honours in Physics), a Diploma of Education and a Graduate Certificate in STEM Education. After a few years working in research, she realised her passion was for education and encouraging students to explore and question the world around them.

Catherine is a specialist STEM teacher in addition to teaching VCE Physics and junior Science. She has also been a VCE Assessor for VCE Physics.

Charlotte Lee

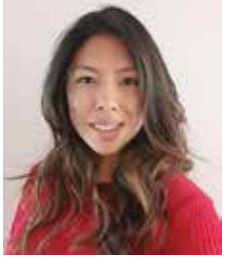

Charlotte Lee has a Bachelor of Science and a Graduate Diploma in Education (Secondary), and has been teaching Mathematics and Science for over 10 years. Charlotte enjoys practical experiments where students can connect with scientific ideas with hands on learning and data collection.

John E. Morley

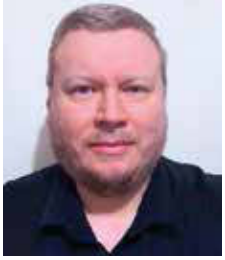

John E. Morley has a Bachelor of Science (Joint Honours in Physics with Astrophysics) and a PhD in X-ray Astrophysics. During his time in research John discovered an interest in education and retrained as a teacher. In 2015, after 18 years of teaching in the UK, John and his family moved to Australia. He is currently the Head of Science at Ballarat Clarendon College, where he teaches VCE Physics and science across a range of ages. John has also been a VCAA assessor for VCE Physics. John is a strong advocate for recruiting more girls and other underrepresented groups to the study of senior Physics.

Frances Na

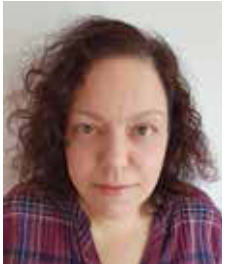

Frances Na graduated from the University of Melbourne, and has been teaching Chemistry, Science and Mathematics for 20 years, in a variety of schools around Asia and Victoria, Australia.

Having recently completed a Master of Education, Frances enjoys designing learning opportunities for her students that are interesting and engaging but also challenging and is always on the lookout for innovative ways to incorporate ICT into her subjects. Frances is currently in the midst of designing a new STEM subject for her school.

Neale Taylor

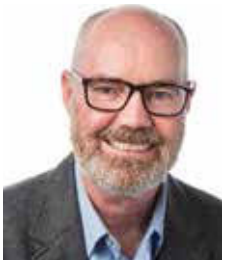

Neale Taylor has a Bachelor of Science (Chemistry and Pure Mathematics) and a Diploma of Education, with over 20-years secondary teaching experience, including two years of teaching the Diploma of Education, Chemistry at RMIT. Neale has authored both junior and senior Chemistry texts and has written and coordinated the VCE Chemistry Trial exams for The Centre for Strategic Education. Having previously enjoyed 14 years as Science publisher at Jacaranda, Neale has returned to authoring to share his enthusiasm and experience of science with the next generation of students.

Ben Williams

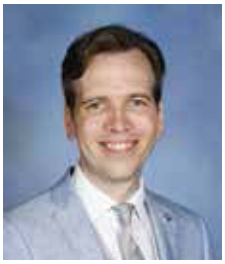

Ben is a former research scientist with a PhD in cancer vaccines. After completing a Graduate Diploma of Teaching he has taught in both the government and independent sectors, and is currently International Baccalaureate Chemistry Lead, and VCE Chemistry and Science teacher at Methodist Ladies' College in Kew. Ben's educational interests centre around embedding clear and rigorous scientific practice in syllabus materials, to prepare students for both further studies in science and to develop their critical analysis skills more broadly.

ABOUT THIS TITLE

New features!

Jacaranda Science Quest Victorian Curriculum Second Edition has been completely revised and updated to help teachers and students navigate the Victorian Curriculum syllabus. The *Jacaranda Science Quest* series is designed to enrich the learning experience and improve learning outcomes for all students. The series is available across a number of digital formats: learnON, eBookPLUS, eGuidePLUS, PDF and iPad app.

DIGITAL					
learnON	**eBookPLUS**	**eGuidePLUS**	**PDF**	**iPad app**	**Print**
An immersive, interactive and flexible online learning course	An electronic version of the student text, with digital resources	Everything in the eBookPLUS plus additional resources designed for teachers	Downloadable PDFs directly from your Jacaranda bookshelf	Access trusted Jacaranda content both online and offline	Printed textbook with free digital access code inside

Teaching Science inquiry skills, sparking curiosity

Science is an engaging, dynamic, inquiry-based subject that provides students with the opportunity to understand the world around them. The understanding of science involves more than understanding concepts; it also involves learning how to inquire, communicate and investigate scientifically. Science inquiry skills (SIS) are integrated throughout, through explicitly targeted SkillBuilders and a dedicated, stand-alone science inquiry topic that introduces students to the key components of predicting, conducting, designing, communicating and evaluating scientific investigations. This topic has been specifically tailored for each year level in content and complexity, to show the progression of inquiry skills throughout students' studies of science. Throughout the topics, students will find links to SIS alongside exercises and activities.

This suite of resources is designed to allow for differentiation, flexible teaching and multiple entry and exit points so teachers can teach their class their way.

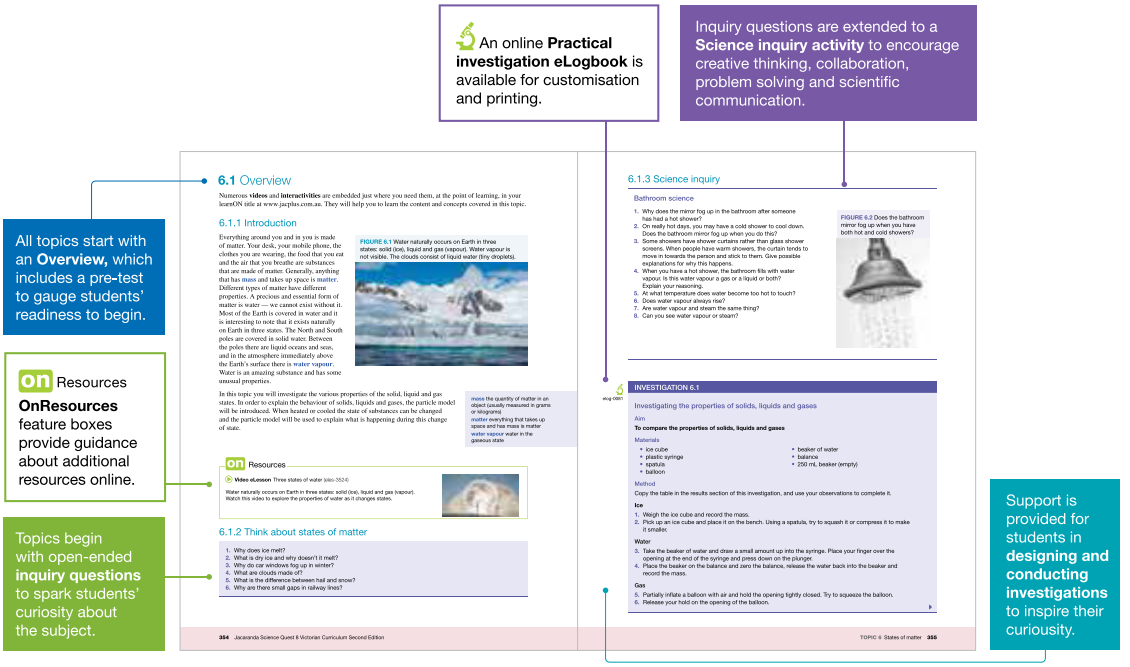

Exercise sets at the end of each subtopic allow students to check and apply their understanding.

Corrective feedback and sample responses are available online for every question.

Questions at 3 levels of difficulty provide differentiation while allowing all students to work on the same subtopic.

Level 1 Try these for initial understanding.

Level 2 Try these when you're feeling more confident.

Level 3 Try these when you're ready to try something harder.

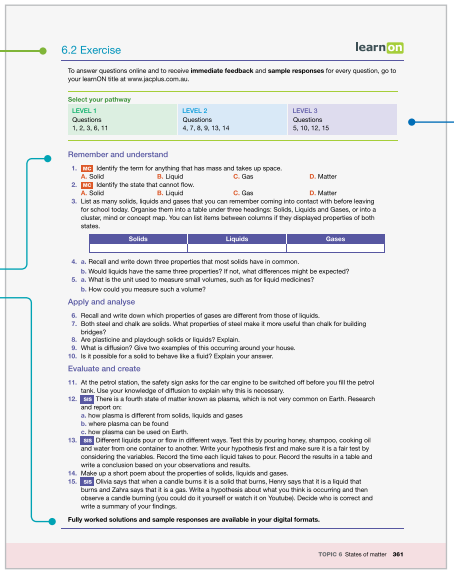

6.2 Exercise

learnON

To answer questions online and to receive **immediate feedback** and **sample responses** for every question, go to your learnON title at www.jacplus.com.au.

Select your pathway

LEVEL 1	LEVEL 2	LEVEL 3
Questions 1, 2, 3, 6, 11	Questions 4, 7, 8, 9, 13, 14	Questions 5, 10, 12, 15

Remember and understand

1. HE Identify the term for anything that has mass and takes up space.
   A. Solid B. Liquid C. Gas D. Matter
2. HE Identify the state that cannot flow.
   A. Solid B. Liquid C. Gas D. Matter
3. List as many solids, liquids and gases that you can remember coming into contact with before leaving for school today. Organise them into a table under three headings: Solids, Liquids and Gases, or into a cluster, mind or concept map. You can list items between columns if they displayed properties of both states.

Solids	Liquids	Gases

4. a. Recall and write down three properties that most solids have in common.
   b. Would liquids have the same three properties? If not, what differences might be expected?
5. a. What is the unit used to measure small volumes, such as for liquid medicines?
   b. How could you measure such a volume?

Apply and analyse

6. Recall and write down which properties of gases are different from those of liquids.
7. Both steel and chalk are solids. What properties of steel make it more useful than chalk for building bridges?
8. Are plasticine and playdough solids or liquids? Explain.
9. What is diffusion? Give two examples of this occurring around your house.
10. Is it possible for a solid to behave like a fluid? Explain your answer.

Evaluate and create

11. At the petrol station, the safety sign asks for the car engine to be switched off before you fill the petrol tank. Use your knowledge of diffusion to explain why this is necessary.
12. HE There is a fourth state of matter known as plasma, which is not very common on Earth. Research and report on:
    a. how plasma is different from solids, liquids and gases
    b. where plasma can be found
    c. how plasma can be used on Earth.
13. HE Different liquids pour or flow in different ways. Test this by pouring honey, shampoo, cooking oil and water from one container to another. Write your hypothesis first and make sure it is a fair test by considering the variables. Record the time each liquid takes to pour. Record the results in a table and write a conclusion based on your observations and results.
14. Make up a short poem about the properties of solids, liquids and gases.
15. HE Olivia says that when a candle burns it is a solid that burns, Henry says that it is a liquid that burns and Zahra says that it is a gas. Write a hypothesis about what you think is occurring and then observe a candle burning (you could do it yourself or watch it on Youtube). Decide who is correct and write a summary of your findings.

Fully worked solutions and sample responses are available in your digital formats.

TOPIC 6 States of matter 361

Practical investigations throughout each topic provide students with opportunities to engage with science and develop an understanding of content and science skills.

Definitions are provided within the content to help students understand key terms; online, definitions are included as clickable pop-up notes.

Content is presented using **age-appropriate language** and a wide range of engaging interactivities, diagrams and images to support concept learning.

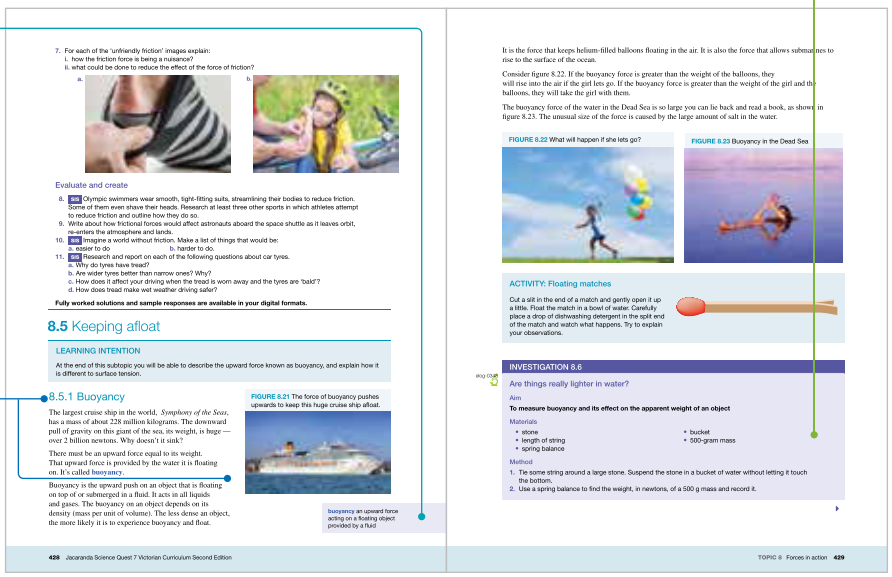

7. For each of the 'unfriendly friction' images explain:
   i. how the friction force is being a nuisance?
   ii. what could be done to reduce the effect of the force of friction?
   a. b.

Evaluate and create

8. SR Olympic swimmers wear smooth, tight-fitting suits, streamlining their bodies to reduce friction. Some of them even shave their heads. Research at least three other sports in which athletes attempt to reduce friction and outline how they do so.
9. Write about how frictional forces would affect astronauts aboard the space shuttle as it leaves orbit, re-enters the atmosphere and lands.
10. SR Imagine a world without friction. Make a list of things that would be:
    a. easier to do b. harder to do.
11. SR Research and report on each of the following questions about car tyres.
    a. Why do tyres have tread?
    b. Are wider tyres better than narrow ones? Why?
    c. How does it affect your driving when the tread is worn away and the tyres are 'bald'?
    d. How does tread make wet weather driving safer?

Fully worked solutions and sample responses are available in your digital formats.

8.5 Keeping afloat

LEARNING INTENTION

At the end of this subtopic you will be able to describe the upward force known as buoyancy, and explain how it is different to surface tension.

8.5.1 Buoyancy

The largest cruise ship in the world, *Symphony of the Seas*, has a mass of about 228 million kilograms. The downward pull of gravity on this giant of the sea, its weight, is huge — over 2 billion newtons. Why doesn't it sink?

There must be an upward force equal to its weight. That upward force is provided by the water it is floating on. It's called **buoyancy**.

Buoyancy is the upward push on an object that is floating on top of or submerged in a fluid. It acts in all liquids and gases. The buoyancy on an object depends on its density (mass per unit of volume). The less dense an object, the more likely it is to experience buoyancy and float.

FIGURE 8.21 The force of buoyancy pushes upwards to keep this huge cruise ship afloat.

buoyancy an upward force acting on a floating object provided by a fluid

429 Jacaranda Science Quest 7 Victorian Curriculum Second Edition

It is the force that keeps helium-filled balloons floating in the air. It is also the force that allows submarines to rise to the surface of the ocean.

Consider figure 8.22. If the buoyancy force is greater than the weight of the balloons, they will rise into the air if the girl lets go. If the buoyancy force is greater than the weight of the girl and the balloons, they will take the girl with them.

The buoyancy force of the water in the Dead Sea is so large you can lie back and read a book, as shown in figure 8.23. The unusual size of the force is caused by the large amount of salt in the water.

FIGURE 8.22 What will happen if she lets go?

FIGURE 8.23 Buoyancy in the Dead Sea

ACTIVITY: Floating matches

Cut a slit in the end of a match and gently open it up a little. Float the match in a bowl of water. Carefully place a drop of dishwashing detergent in the split end of the match and watch what happens. Try to explain your observations.

eloq 0086

INVESTIGATION 8.6

Are things really lighter in water?

Aim

To measure buoyancy and its effect on the apparent weight of an object

Materials

- stone
- length of string
- spring balance
- bucket
- 500-gram mass

Method

1. Tie some string around a large stone. Suspend the stone in a bucket of water without letting it touch the bottom.
2. Use a spring balance to find the weight, in newtons, of a 500 g mass and record it.

TOPIC 6 Forces in action 429

Resource summaries for each topic help teachers and students to find online resources easily and quickly.

A **range of questions** and a post-test are available online and in print to test students' understanding of the topic.

Summaries and key terms are available in every topic review.

An online **eWorkbook** is available for customisation and printing. It contains numerous worksheets including a literacy builder, a student learning matrix and opportunities for reflection to encourage students to take ownership of their learning.

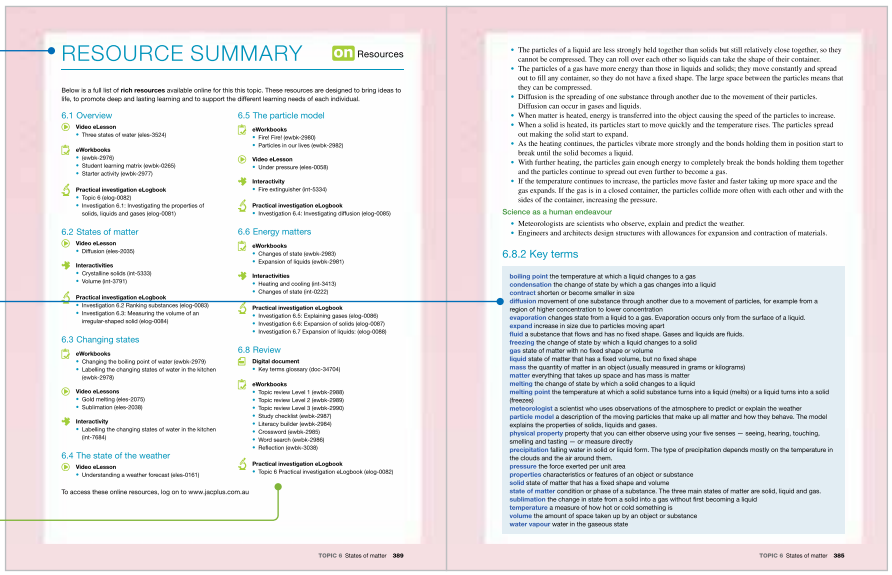

RESOURCE SUMMARY

on Resources

Below is a full list of **rich resources** available online for this this topic. These resources are designed to bring ideas to life, to promote deep and lasting learning and to support the different learning needs of each individual.

6.1 Overview

Video eLesson
- Three states of water (eles-3524)

eWorkbooks
- (ewbk-2976)
- Student learning matrix (ewbk-0265)
- Starter activity (ewbk-2977)

Practical investigation eLogbook
- Topic 6 (elog-0082)
- Investigation 6.1: Investigating the properties of solids, liquids and gases (elog-0081)

6.2 States of matter

Video eLesson
- Diffusion (eles-2035)

Interactivities
- Crystalline solids (int-5333)
- Volume (int-3791)

Practical investigation eLogbook
- Investigation 6.2: Ranking substances (elog-0083)
- Investigation 6.3: Measuring the volume of an irregular-shaped solid (elog-0084)

6.3 Changing states

eWorkbooks
- Changing the boiling point of water (ewbk-2979)
- Labelling the changing states of water in the kitchen (ewbk-2978)

Video eLessons
- Gold melting (eles-2075)
- Sublimation (eles-2038)

Interactivity
- Labelling the changing states of water in the kitchen (int-7684)

6.4 The state of the weather

Video eLesson
- Understanding a weather forecast (eles-0161)

6.5 The particle model

eWorkbooks
- First Fief (ewbk-2980)
- Particles in our lives (ewbk-2982)

Video eLesson
- Under pressure (eles-0058)

Interactivity
- Fire extinguisher (int-5334)

Practical investigation eLogbook
- Investigation 6.4: Investigating diffusion (elog-0085)

6.6 Energy matters

eWorkbooks
- Changes of state (ewbk-2983)
- Expansion of liquids (ewbk-2981)

Interactivities
- Heating and cooling (int-3413)
- Changes of state (int-0222)

Practical investigation eLogbook
- Investigation 6.5: Explaining gases (elog-0086)
- Investigation 6.6: Expansion of solids (elog-0087)
- Investigation 6.7 Expansion of liquids: (elog-0088)

6.8 Review

Digital document
- Key terms glossary (doc-34704)

eWorkbooks
- Topic review Level 1 (ewbk-2988)
- Topic review Level 2 (ewbk-2989)
- Topic review Level 3 (ewbk-2990)
- Study checklist (ewbk-2987)
- Literacy builder (ewbk-2984)
- Crossword (ewbk-2985)
- Word search (ewbk-2986)
- Reflection (ewbk-3038)

Practical investigation eLogbook
- Topic 6 Practical investigation eLogbook (elog-0082)

To access these online resources, log on to www.jacplus.com.au

TOPIC 6 States of matter 389

- The particles of a liquid are less strongly held together than solids but still relatively close together, so they cannot be compressed. They can roll over each other so liquids can take the shape of their container.
- The particles of a gas have more energy than those in liquids and solids; they move constantly and spread out to fill any container, so they do not have a fixed shape. The large space between the particles means that they can be compressed.
- Diffusion is the spreading of one substance through another due to the movement of their particles. Diffusion can occur in gases and liquids.
- When matter is heated, energy is transferred into the object causing the speed of the particles to increase.
- When a solid is heated, its particles start to move quickly and the temperature rises. The particles spread out making the solid start to expand.
- As the heating continues, the particles vibrate more strongly and the bonds holding them in position start to break until the solid becomes a liquid.
- With further heating, the particles gain enough energy to completely break the bonds holding them together and the particles continue to spread out even further to become a gas.
- If the temperature continues to increase, the particles move faster and faster taking up more space and the gas expands. If the gas is in a closed container, the particles collide more often with each other and with the sides of the container, increasing the pressure.

Science as a human endeavour

- Meteorologists are scientists who observe, explain and predict the weather.
- Engineers and architects design structures with allowances for expansion and contraction of materials.

6.8.2 Key terms

boiling point the temperature at which a liquid changes to a gas
condensation the change of state by which a gas changes into a liquid
contract shorten or become smaller in size
diffusion movement of one substance through another due to a movement of particles, for example from a region of higher concentration to lower concentration
evaporation changes state from a liquid to a gas. Evaporation occurs only from the surface of a liquid.
expand increase in size due to particles moving apart
fluid a substance that flows and has no fixed shape. Gases and liquids are fluids.
freezing the change of state by which a liquid changes to a solid
gas state of matter with no fixed shape or volume
liquid state of matter that has a fixed volume, but no fixed shape
mass the quantity of matter in an object (usually measured in grams or kilograms)
matter everything that takes up space and has mass is matter
melting the change of state by which a solid changes to a liquid
melting point the temperature at which a solid substance turns into a liquid (melts) or a liquid turns into a solid (freezes)
meteorologist a scientist who uses observations of the atmosphere to predict or explain the weather
particle model a description of the moving particles that make up all matter and how they behave. The model explains the properties of solids, liquids and gases.
physical property property that you can either observe using your five senses — seeing, hearing, touching, smelling and tasting — or measure directly
precipitation falling water in solid or liquid form. The type of precipitation depends mostly on the temperature in the clouds and the air around them.
pressure the force exerted per unit area
properties characteristics or features of an object or substance
solid state of matter that has a fixed shape and volume
state of matter condition or phase of a substance. The three main states of matter are solid, liquid and gas.
sublimation the change in state from a solid into a gas without first becoming a liquid
temperature a measure of how hot or cold something is
volume the amount of space taken up by an object or substance
water vapour water in the gaseous state

TOPIC 6 States of matter 385

ACCESS ALL OF YOUR ONLINE RESOURCES

Using learnON

The *Jacaranda Science Quest Victorian Curriculum* series learnON resources provide an immersive digital learning platform that provides teachers with valuable insights into their students' learning and engagement. Hundreds of engaging videos and interactivities are embedded just where you need them — at the point of learning. learnON provides a deeper, richer and more meaningful teaching and learning experience for educators and their students in today's digital world, with important additional features that allow you to assign, mark and track student work. The platform can monitor and report progress in real time to give you immediate insights into student achievement. This helps you to easily isolate areas in which students (or groups of students) need additional support or extension.

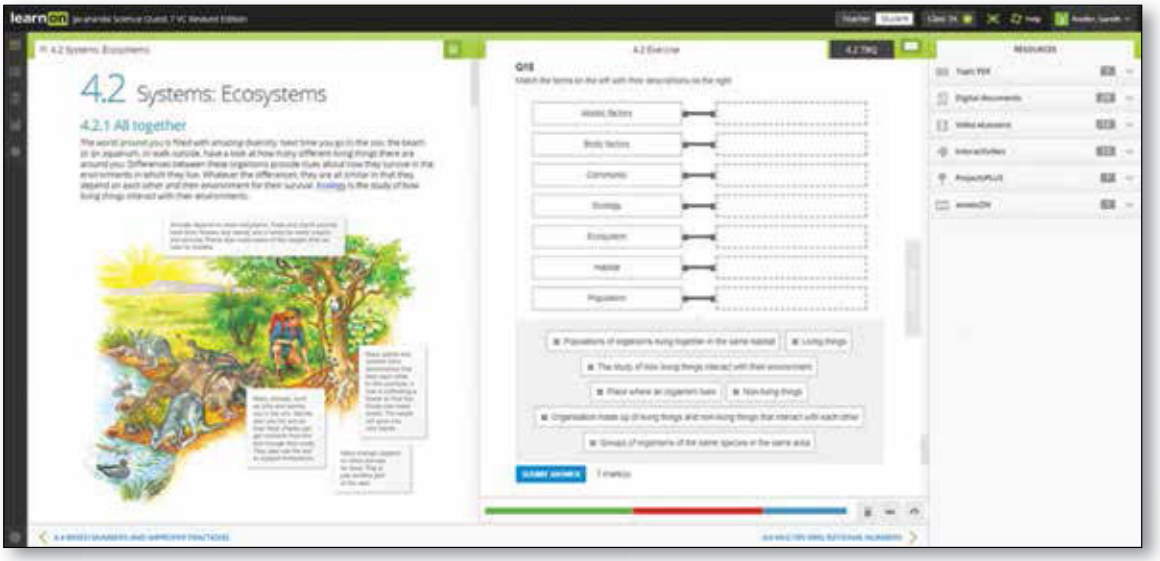

The learnON platform gives you the control over your students' learning pathways.

Some of the many benefits of the learnON platform include:

- online questions with a 1 : 1 correspondence to questions in print
- real-time immediate corrective feedback and fully worked solutions for every question to help students get unstuck
- a new side-by-side lesson view, enabling access to reading content and question sets on one screen
- hundreds of videos and interactivities to bring concepts to life
- customisable course content, giving teachers more flexibility to create their own course
- the ability to connect students and teachers in a class group
- the ability to separate a class into subgroups, making differentiation simpler
- dashboards to track progress
- immediate insight into student progress and performance using the Results page
- the ability to send important documents to the class
- formative and summative assessments.

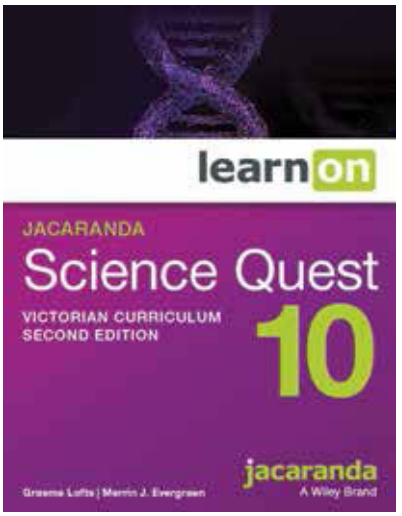

Customise student learning

At Jacaranda, we understand that no-one knows your students' learning needs better than you. With learnON, you can tailor each task and assign it to individual students, create your own groups or assign to the whole class. You have complete control over assigning questions or tasks for each student, whether they are for practice or assessment, due dates and when students have access to results.

You also have the ability to hide specific parts of the reading content from student view, to allow for closed-book tests or to create your own pathway through the material for your class.

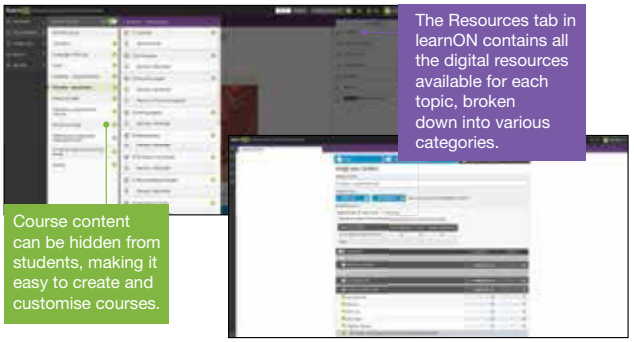

Track activity

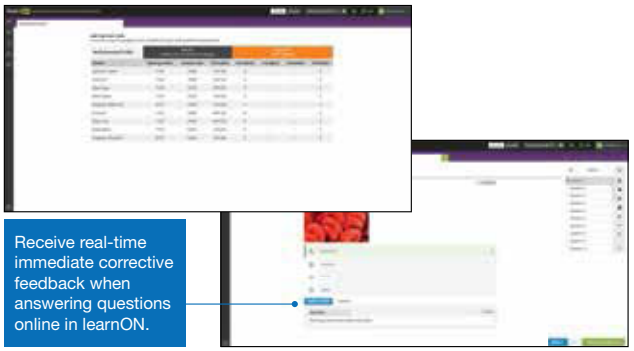

The learnON platform provides real-time summaries of student activity. At a glance, you can see how long a student spends reading content pages, how many question-sets they have attempted and their progress with assessment tasks.

Provide meaningful feedback — quickly and easily

The learnON platform also provides an easy-to-navigate marking interface that allows you to see student responses, comment on and mark their work.

Gain deep insights into student performance

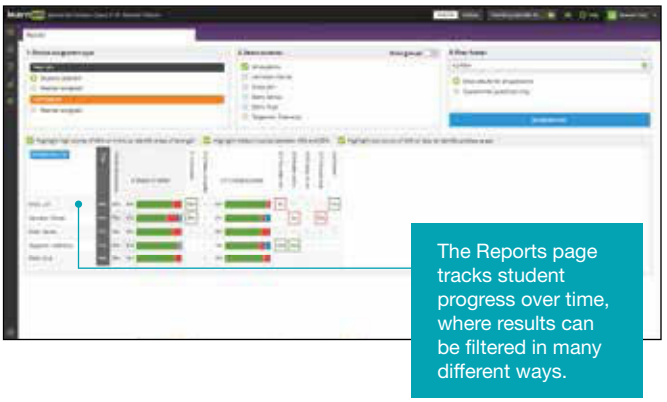

You also have access to detailed reports on student progress that allow you to filter results for specific skills or question types. With learnON, you can show students (or their parents or carers) their own assessment data in fine detail. You can filter their results to show their development with each proficiency strand, skill, topic or subtopic. Results are also colour-coded to help students understand their strengths and weaknesses at a glance.

Keep track of your 'to do' list

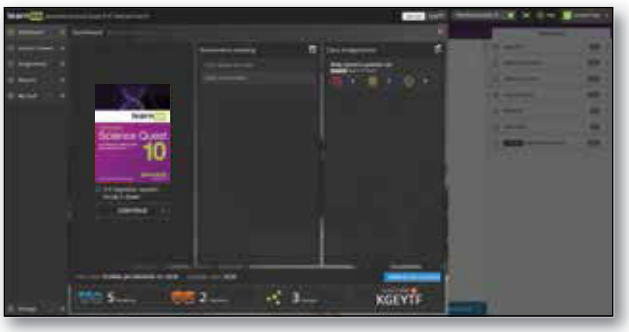

The learnON dashboard gives students and teachers a clear picture of their progress throughout the year. For teachers, it provides a visual summary of upcoming assessment deadlines, student submissions waiting to be marked and overdue tasks. For students, it providers reminders of due dates and notifications about the availability of feedback and marked tasks.

NEW in the *Jacaranda Science Quest* VC series

eWorkbook for Science Quest

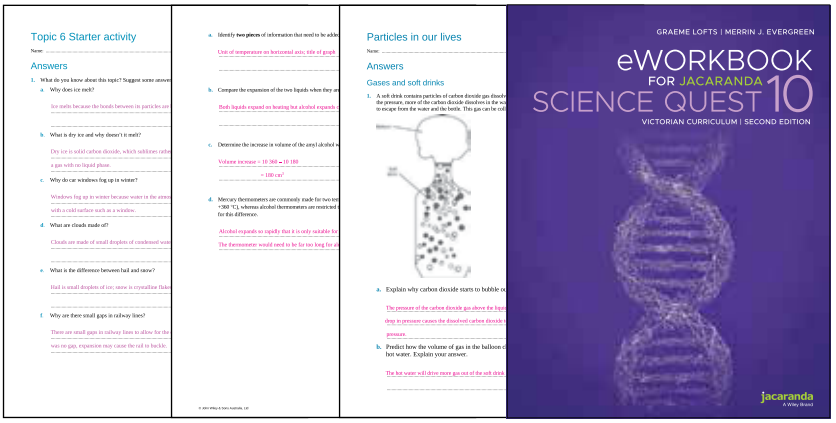

The **eWorkbook** is the perfect companion to the series, adding another layer of individualised learning opportunities for students, and catering for multiple entry and exit points in student learning. The eWorkbook also features fun and engaging activities for students of all abilities and offers a space for students to reflect on their own learning.

The new eWorkbook and eWorkbook solutions are available as downloadable PDFs or customisable Word documents in learnON.

Practical Investigation eLogbook for *Science Quest*

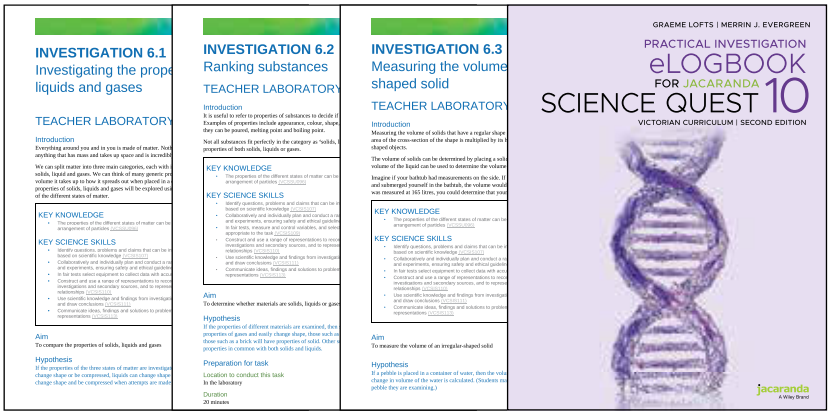

The **practical investigation eLogbook** ignites curiosity through science investigation work, with an extensive range of exciting and meaningful practical investigations. Aligned with the scientific method, students can develop rich science inquiry skills in conducting scientific investigations and communicating their findings, allowing them to truly think and act like scientists!

The practical investigation eLogbook is supported with an unrivalled teacher and laboratory guide, which provides suggestions for differentiation and alteration, risk assessments, expected practical results and exemplary responses.

teachON

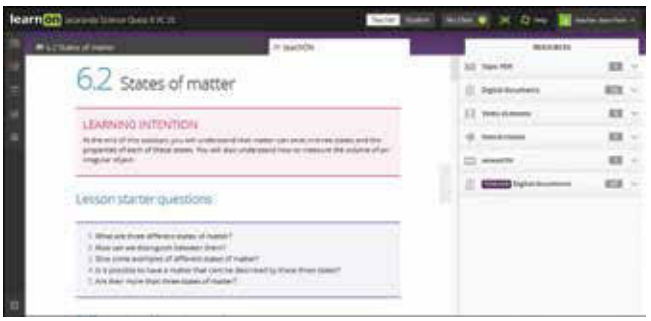

teachON offers teachers time-saving support and inspiration, with ready-made lesson plans, practical teaching advice, differentiated work programs, extensive practical and lab support and customisable assessment. With access to the learnON platform, teachers also receive immediate insights into their students' performance and engagement.

ACKNOWLEDGMENTS

The authors and publisher would like to thank the following copyright holders, organisations and individuals for their assistance and for permission to reproduce copyright material in this book.

The Victorian Curriculum F–10 content elements are © VCAA, reproduced by permission. The VCAA does not endorse or make any warranties regarding this resource. The Victorian Curriculum F–10 and related content can be accessed directly at theVCAA website. VCAA does not endorse nor verify the accuracy of the information provided and accepts no responsibility for incomplete or inaccurate information. You can find the most up to date version of the Victorian Curriculum at http://victoriancurriculum.vcaa.vic.edu.au.

• © totojang1977 / Shutterstock: 1 • © Bettmann / Getty Images: 2 • © 12_tribes / Shutterstock : 4 • © WIkipedia Commons: 5 (bottom) • © Getty Images / Time life Pictures / Bill Pierce: 5 (top) • © Monkey Business Images / Shutterstock: 6, 149 • © Prussia Art / Shutterstock: 10 • © Plateresca / Shutterstock: 14 • © Feng Yu / Shutterstock: 15 • © Crevis / Shutterstock: 17 (top) • © DTKUTOO / Shutterstock.com: 17 (bottom) • © RGB Ventures / SuperStock / Alamy Stock Photo: 20 (top) • © View Stock / Getty Images: 20 (bottom) • © retro67 / Shutterstock: 25 • © Pascale Warnant. Photograph in banner c Julie Stanton: 26 • © Derek Brumby / Shutterstock: 28 • © Matej Kastelic / Shutterstock: 30 • © desdemona72 / Shutterstock: 31 • © NatalieIme / Shutterstock: 32 (top), 364 (bottom) • © photong / Shutterstock: 32 (bottom) • © Toa55 / Shutterstock: 41 • © Tupungato / Shutterstock: 43 • © Vernier Software & Technology Used with permission: 52 (top), 52 (bottom) • © Wikipedia Commons: 59, 126, 207, 208 (bottom), 209, 265 (bottom), 272 (left), 494 (bottom), 502 • © Explode / Shutterstock: 63 • © LuckyBall / Shutterstock: 64 • © Ody_Stocker / Shutterstock: 69 (top), 114 (top), 114 (bottom), 367 (bottom), 368 • © Power and Syred / Science Photo Library / Getty Images: 69 (bottom) • © Dr. R E Rowland: 70 (top) Preeda340 / Shutterstock: 70 (bottom) • © National Human Genome Research Institute: 70 (top) • © AAP Image / EPA / Toni Albir: 72 • © Kateryna Kon / Shutterstock: 73 • © Biophoto Associates / Science Source: 75, 76 • © Dept. of Clinical Cytogenetics, Addenbrookes Hospital / Science Photo Library: 77 • © National Library of Medicine: 78 (bottom), 78 (top), 80 (top) • © Science Photo Library / Getty Images: 79 (top), 80 (bottom), 80 (bottom), 94, 241 (bottom), 395 • © Soleil Nordic / Shutterstock: 79 (bottom), 88 • © Antonov Maxim / Shutterstock: 86 • © gstraub / Shutterstock: 89 (top) • © VectorMine / Shutterstock: 89 (bottom), 298, 456, 460 • © H Art / Shutterstock: 90, 102 • © wonderisland / Shutterstock: 95 • © Clker free Vecor images / Pixabay: 96 (bottom) • © Prawny / Pixabay: 96 (top) • © belander / Shutterstock: 96 (bottom) • © barbaliss / Shutterstock: 96 (top) • © stockakia / Shutterstock: 96 (bottom) • © Zuzanae / Shutterstock: 98 (top) • © kavzov / Shutterstock: 98 (bottom) • © shutterstock / zuzanae: 100 • © Celine Morey: 105 • © Based on information taken from https://neuroendoimmune.wordpress.com/2014/03/27/dna-rna-snp-alphabet-soup-or-an-introduction-to-genetics/: 106 • © ellepigrafica / Shutterstock: 107 • © Designua / Shutterstock: 111, 400 (bottom) • © Jose Calvo / Science Photo Library: 112 • © Emre Terim / Shutterstock: 113, 156, 459 (bottom) • © danylyukk1 / Shutterstock: 116, 459 (top) • © Pr. G Gimenez-Martin / Science Photo Library: 120 (bottom), 120 (top), 120 (middle), 120 (bottom) • © Ryan McVay / Getty Images: 121 • © Vladimir Gjorgiev / Shutterstock: 123 (top) • © Carl Stewart / Shutterstock: 123 (middle) • © Dan Kosmayer / Shutterstock: 123 (bottom) • © Champion studio / Shutterstock: 123 (bottom) • © Photodisc: 123 (top) • © Voyagerix / Shutterstock: 130 • © BlueRingMedia / Shutterstock: 146 • © S.Vidal / Shutterstock: 148 • © science photo / Shutterstock: 151 • © Dr. Brad Mogen, Visuals Unlimited / Science Photo Library: 157 • © Meletios Verras / Shutterstock: 161 (top) • © Bartosz Budrewicz / Shutterstock: 161 (bottom) • © World History Archive / Alamy Stock Photo: 166 • © Mike Kuiper: 168 Pong Wira / Shutterstock: 187 • © Weiss et al / Nature Microbiology: 189 • © udaix / Shutterstock: 192 • © Creative Commons: 193, 208 (top), 426 • © Erik Lam / Shutterstock: 196 • © Prostock-studio / Shutterstock: 197< Bullet symbol> © Fancy Tapis / Shutterstock: 199 • © sunsetman / Shutterstock: 200 • © BioNinja: 201 • © Flaxphotos / Shutterstock: 202 (top) • © Nasky / Shutterstock: 202 (bottom) • © Wikipedia Commons: 210 • © The Print Collector / Alamy Sock Photo: 211 (top) • © Wolf Suschitzky / Time & Life Pictures / Getty Images: 211 (bottom) • © Wilm Ihlenfeld / Shutterstock: 213 • © Davem Hunt Photography / Shutterstock: 215 • © Mares Lucian / Shutterstock: 216 (top) • © FiledIMAGE / Shutterstock: 216 (bottom) • © Kateryna Kon / Shutterstock: 217 • © Biosphoto / AUSCAPE All rights reserved: 221 • © Kristian Bell / Shutterstock.com:

224 • © SariMe / Shutterstock: 225 • © Howard Sandler / Shutterstock: 226 (left) • © Arto Hakola / Shutterstock: 226 (right) • © William Cushman / Shutterstock: 228 • © Bruce Baron / Shutterstock: 229 • © Bruce Baron / Shutterstock: 231 • © Centre for Australian National Biodiversity Research: 238 • © Alamy Stock Photo / Sabena Jane Bl: 240 (top) • © Flak Kienas, 2009 Used under License from Shutterstock.com: 240 (middle) • © Zadiraka Evgenii / Shutterstock: 240 (middle) • © Claude Huot / Shutterstock: 240 (bottom) • © Zadiraka Evgenii / Shutterstock: 241 (top) • © fotosub / Shutterstock: 241 (left) • © Breck P. Kent / Shutterstock: 241 (right) • © Lourens Smak / Alamy Stock Photo: 245 • © Richard T. Nowitz / Corbis: 248 • © DreamBig / DreamBig / Shutterstock: 250 (top) • © Aldona Griskeviciene / Shutterstock: 250 (bottom) • © Emre Terim / Shutterstock: 251 • © Roger Ressmeyer / Corbis / VCG: 253 • © Aaron Amat / Shutterstock: 258 (top) • © Science Photo Library / Getty Australia: 258 (bottom) • © becominghuman.org and the Institute of Human Origins: 259 • © Maayan Harel: 260 (top) • © Javier Trueba / MSF / Science Photo: 260 (bottom) • © Getty Images / Stocktrek Images: 262 • © Victor Suarez Naranjo / Shutterstock: 264 • © Dan Harley: 265 (top) • © Out of Copyright: 266 • © Museum Victoria: 267 (bottom) • © Source: Museums Victoria / Photo: 267 (top) • © Andrey Nekrasov / Alamy Stock Photo: 272 (top) • © Patrick Krug: 272 (right) • © Department of Industry, Innovation and Science: 274 (left) • © Prime Ministers Prizes for Science, administered by the Australia Government Department of Industry, Innovation and Science: 274 (right) • © Laguna Design / Science Photo Library: 289 • © Ventin / Shutterstock.com: 290 • © Based on 'Isotones – Nuclides," accessed July 2020, https://www.nuclear-power.net/nuclear-power/reactor-physics/atomic-nuclear-physics/atom-properties-of-atoms/nuclides/isotones-nuclides/: 297 • © images and videos / Shutterstock: 299 • © John Wiley & Sons Australia / Photo by Coo-ee Picture Library: 300 (top) • © Olivier Le Queinec / Shutterstock: 300 (bottom) • © John Wellings / Alamy Stock Photo: 296 • © VectorMine / Shutterstock: 307, 430 • © Inna Bigun / Shutterstock: 311, 455 • © Simon Stone / Alamy Australia Pty Ltd: 312 • © trgrowth / Shutterstock: 314 • © Vasilyev / Shutterstock: 318 (top) • © molekuul_be / Shutterstock: 318 (middle) • © Michael Coddington / Shutterstock: 318 (bottom) • © Steve Cymro / Shutterstock: 322, 334 • © magnetix / Shutterstock: 325 • © Jkwchui: 326 (top) • © Steffen Foerster / Shutterstock: 326 (bottom) • © Turtle Rock Scientific / Science Source: 330 • © David M. Phillips / Science Photo Library: 353 • © Dima Zel / Shutterstock: 354 • © glyn / Shutterstock: 355 (left) • © NASA: 355 (top), 481 (bottom) • © efecreata mediagroup / Shutterstock: 355 (middle) • © NoPainNoGain / Shutterstock: 355 (bottom) • © Lindsey Moore / Shutterstock: 362 • © udaix / Shutterstock: 364 (top) • © Rovenko / Shutterstock: 365 (top) • © Mia Garrett / Shutterstock: 365 (bottom) • © Standard Studio / Shutterstock: 367 (top), 367 (middle) • © Orlando_Stocker / Shutterstock: 367 (middle) • © Platinum Photographer / Shutterstock: 367 (middle) • © Albert Russ / Shutterstock: 372 • © Paula Cobleigh / Shutterstock: 373 • © Akarat Phasura / Shutterstock: 376 (top) • © chromatos / Shutterstock: 376 (bottom) • © Delpixel / Shutterstock: 378 • © Steve Cymro / Shutterstock: 380 • © Ihor Matsiievskyi / Shutterstock: 383 • © Maxal Tamor / Shutterstock: 386 • © Science Photo Library: 388, 404, 453 • © AGL Energy Ltd: 389 • © Istimages / Shutterstock: 392 • © Shcherbakov Ilya / Shutterstock: 393 (right) • © design56 / Shutterstock: 393 (right) • © Evikka / Shutterstock: 393 (left) • © Bacsica / Shutterstock: 394 (top) • © Binikins / Shutterstock: 394 (bottom) • © Adam J / Shutterstock: 399 • © BGSmith / Shutterstock: 400 (top) • © Africa Studio / Shutterstock: 408 (top) • © XXLPhoto / Shutterstock: 408 (bottom) • © SantaGig / iStock / Getty Images: 409 • © Sergey Nivens / Shutterstock: 414 • © Primož CiglerShutterstock: 417 • © Charles Lillo / Shutterstock: 423 • © Bettman / Getty Images: 436 • © Encyclopaedia Britannica / Getty Images: 437 • © Manamana / Shutterstock: 439 • © Stocktrek / Getty Images: 441 • © Marcel Clemens / Shutterstock: 442 • © Stuart Hay: 443 • © Parabol Studio / Shutterstock: 451 • © kamilpetran / Shutterstock: 452 • © emerald_media / Shutterstock: 463 • © Denis Zhitnik / Shutterstock: 457 • © NASA: 468, 480 • © Nasky / Shutterstock: 469 • © NOAA Climate.gov: 471, 478, 479 (top), 483 • © Taken from https://theconversation.com/a-current-affair-the-movement-of-ocean-waters-around-australia-96779 Ems Wijeratne/Charitha Pattiaratchi/Roger Proctor: 472 • © Katey Walter Anthony/University of Alaska Fairbanks/NASA: 479 (bottom) • © Based on information taken from Our World in Data: 481 (top) • © Provided courtesy of University of Wisconsin-Madison Space Science and Engineering Center: 482 • © University Corporation for Atmospheric Research: 484 • © Based on information taken from U.S. Geological Survey: 485 • © Anette Holmberg / Shutterstock: 488 • © IanRedding / Shutterstock: 492 (bottom) • © Tom Reeves Photo / Shutterstock: 492 (top) • © Based on data from Scott, J.M. 2008. Threats to Biological Diversity: Global, Continental, Local U.S. Geological Survey, Idaho Cooperative Fish and Wildlife, Research Unit, University of Idaho: 494 (top) • © jeremy sutton-hibbert / Alamy Stock Photo: 495 (top)

• © Based on information sourced from IPCC Report: 495 (bottom) • © GSA Today, James Balog, and the Extreme Ice Survey: 496 • © Based on the information taken from the U.S Department of Agriculture USDA and National Agriculture Statistic Services NASS: 498 • © Andrew Zarivny / Shutterstock: 499 Fabio Ximenes: 500 (top) • © www.naturallywood.com: 500 (middle) • © Susan Flashman / Shutterstock: 500 (bottom) • © RAYphotographer / Shutterstock: 509 (bottom) • © mindroom14 / Shutterstock: 509 (top) • © EastVillage Image / Shutterstock: 511 • © VIAVAL / Shutterstock: 520 • © elina / Shutterstock: 521 • © Ivan Garcia / Shutterstock: 530 • © chartphoto / Shutterstock: 531 • © Zeljiko Radojko / Shutterstock: 532 (left) • © Dorling Kindersley / UIG / Alamy Stock Photo: 532 (bottom) • © Golden Sikorka / Shutterstock: 532 (top) • © Brett Costello / Newspix: 533 • © Petar An / Shutterstock: 534 • © Digital Storm / Shutterstock: 536 • © ducu59us / Shutterstock: 542 • © Fouad A. Saad / Shutterstock: 544 • © David Hilcher / Shutterstock: 545 • © Wikimedia Commons: 549 • © FCG / Shutterstock: 553 • © Artsiom Petrushenka / Shutterstock: 555 • © Vadim.Petrov / Shutterstock: 556 • © haryigit / Shutterstock: 557 (top) • Designua / Shutterstock: 557 (bottom), 564 • © DarioZg / Shutterstock: 560 (top) • Shutterstock / wellphoto: 560 (bottom) • Alex Mit / Shutterstock: 561 • © ilkercelik / Shutterstock: 565 • © sonya etchison / shutterstock: 566 • © Benoist / Shutterstock: 568 • © conrado / Shutterstock: 569

Every effort has been made to trace the ownership of copyright material. Information that will enable the publisher to rectify any error or omission in subsequent reprints will be welcome. In such cases, please contact the Permissions Section of John Wiley & Sons Australia, Ltd.

1 Investigating science

LEARNING SEQUENCE

1.1 Overview 2
1.2 Thinking flexibly 4
1.3 Science and ethics 13
1.4 Designing and conducting your own investigation 23
1.5 **SkillBuilder** — Controlled, dependent and independent variables ..... online only
1.6 **SkillBuilder** — Writing an aim and forming a hypothesis ..... online only
1.7 **SkillBuilder** — Measuring and reading scales ..... online only
1.8 **SkillBuilder** — Creating a simple column or bar graph ..... online only
1.9 **SkillBuilder** — Drawing a line graph ..... online only
1.10 Sample scientific investigation 39
1.11 Using secondary sources to draw conclusions 42
1.12 Using spreadsheets 45
1.13 **SkillBuilder** — Using a spreadsheet ..... online only
1.14 Using data loggers and databases 51
1.15 Review 55

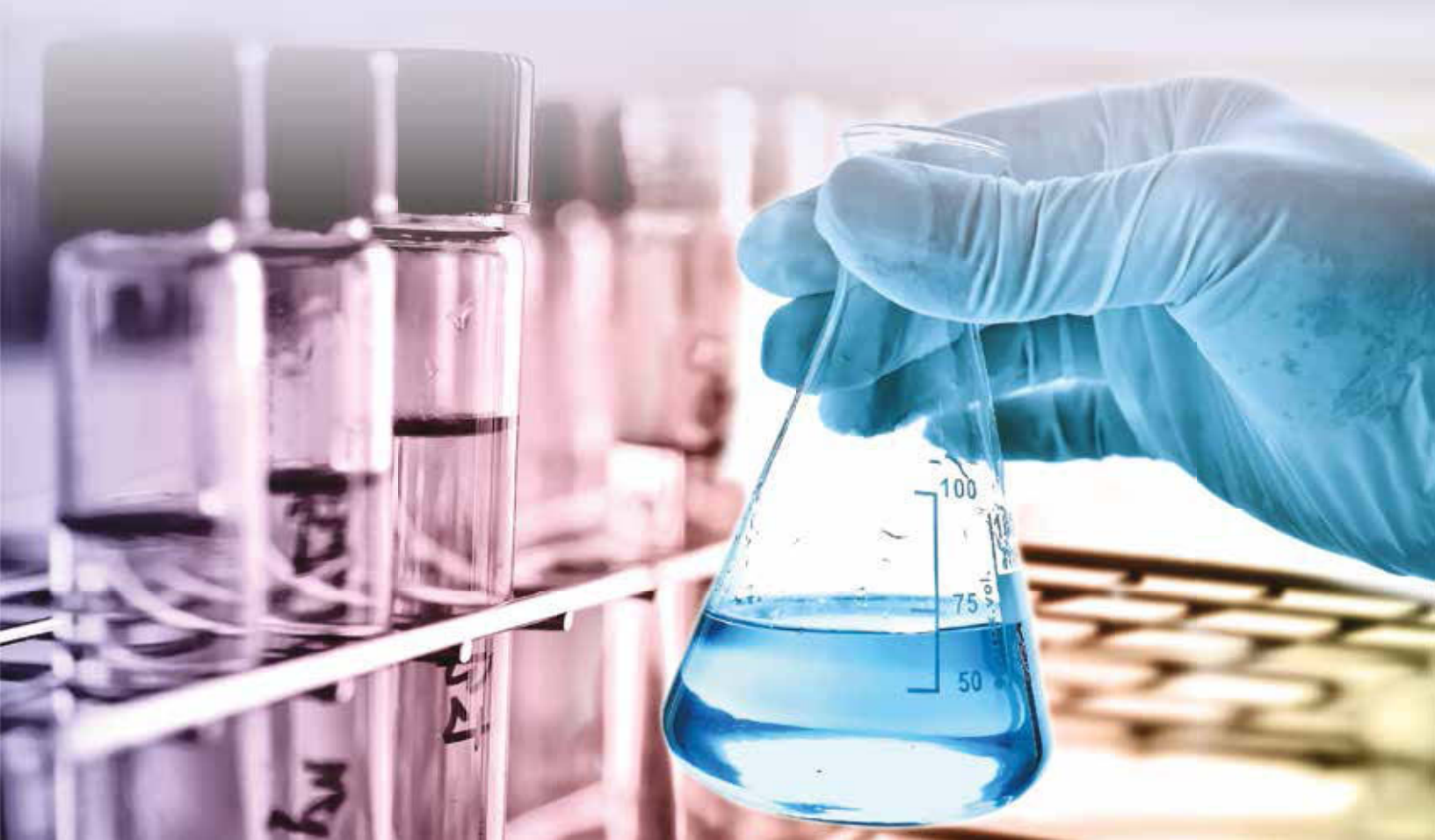

1.1 Overview

Numerous **videos** and **interactivities** are embedded just where you need them, at the point of learning, in your learnON title at www.jacplus.com.au. They will help you learn the content in this topic.

1.1.1 Introduction

Are you ethical? Does it matter? What influences your opinions, values and beliefs? How do your attitudes affect when, how and why you learn? How and why do you think the way that you do? Is it ever worth changing your mind? Why doesn't everyone think the same way as you do? Who are you and who are you yet to become?

These questions are all important to consider in science, not just when considering the content, but in the way you conduct investigations. The way you formulate investigation questions, design experiments, conduct investigations and form conclusions is often influenced by opinions, values and beliefs. It is important to ensure that these are considered to ensure accurate and valid data is obtained and findings are free of bias.

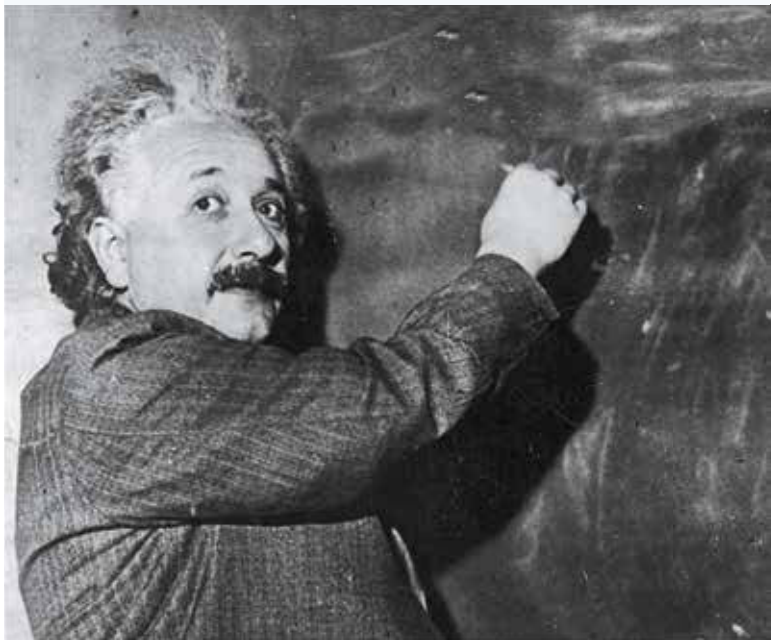

FIGURE 1.1 Einstein's theories were used to develop nuclear weapons — something he ethically opposed.

on Resources

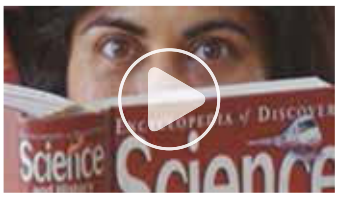

Video eLesson Meet Professor Veena Sahajwalla (eles-1071)

Watch this video to learn about Professor Veena Sahajwalla, a leading expert in the field of recycling science, and founding director of the Centre for Sustainable Materials Research & Technology at UNSW. She is producing a new generation of green materials, products and resources made entirely, or primarily, from waste.

1.1.2 Think about science

1. Are there any examples of scientists altering their results in a scientific investigation?
2. What recent discoveries have allowed for more accurate results in investigations to be obtained?
3. Can unethical behaviour ever be justified?
4. How can simulations and models be used in investigations?
5. Is all secondary information on the internet accurate?
6. Who owns genetic material?
7. Is it your DNA or your environment that determines your beliefs and opinions?

1.1.3 Science inquiry

What makes good news?

We live in an age of information. In fact, you are continually being bombarded by it! How can you begin to make sense of all the information you receive? How can you better evaluate it? How can you incorporate this new information into what you already know to develop a better understanding of the world in which you live?

To effectively evaluate articles in the media you need to be able to determine what the facts are, and consider the type of journalism, the quality of writing and the article's ability to effectively present its message.

Read the article headlines and opening paragraphs provided, and then answer the following questions.

1. For each article, consider the following.
   - a. What do you think the article is about?
   - b. What type of article do you think it is? Is it:
     - i. sensational
     - ii. informative
     - iii. entertaining
     - iv. thought provoking?
   - c. Use the internet to find further content from each article and find out more about the story by using search parameters such as the article headline and newspaper source.
   - d. Analyse the language and style of writing used in the article. What kind of audience do you think this article was written for?
   - e. Do you think you need to be a scientist to understand what the author is writing about?
   - f. Did the article headline grab your attention and make you want to read more? If not, how could it be improved?
   - g. Research one of the events or issues mentioned and write your own article about it. Collate the class articles into a journal or newspaper.
2. The first of these articles was written more than ten years ago.
   - a. What types of environmental and scientific problems did people face at the time?
   - b. Are they similar or different to those we face today?
   - c. Use the internet to find out more about the following issues mentioned in the articles:
     - i. carbon tax
     - ii. China syndrome
     - iii. nuclear power
     - iv. millennium bug.
   - d. How do you think people's opinions of the above issues have changed in the past ten years? Justify your answer.

That white-hot ball-bearing in the sky

Our supposedly middle-aged sun has been behaving like an adolescent of late, hurling huge clouds of particles at us after its face broke out in spots.

The Sydney Morning Herald

'Bang' when a nuclear reactor fails

There is no such thing as fail-safe nuclear power, science commentator Karl Kruszelnicki said yesterday.

'Nuclear reactors are not fail-safe. They won't fail in a safe way. They can go bang as Chernobyl did,' Dr Kruszelnicki said.

Herald Sun

Nuclear crisis is no longer fiction

The nightmare scenario for Japan's crippled nuclear power plants is the so-called China syndrome.

The Hollywood movie *The China Syndrome* portrayed a near-meltdown of nuclear fuel rods in a US reactor.

Herald Sun

Millennium bug melee misses the true degree of our challenge

Tim Flannery's 1000-year carbon concession is a straw man that will no doubt burn brightly throughout the highly contested carbon tax debate.

The Australian

on Resources

eWorkbooks	Topic 1 eWorkbook (ewbk-6530) Student learning matrix (ewbk-6534) Starter activity (ewbk-6532)
Practical investigation eLogbook	Topic 1 Practical investigation eLogbook (elog-0737)
learnon	Access and answer an online Pre-test and receive **immediate corrective feedback** and **fully worked solutions** for all questions.

1.2 Thinking flexibly

LEARNING INTENTION

At the end of this subtopic you will be able to explain and provide examples of thinking (both flexibly and critically) in science, and describe the influence of attitudes and behaviours to the refinement of theories over time.

1.2.1 Thinking with an open mind

'One thing only I know, and that is that I know nothing.' This statement is often linked to a Greek philosopher called Socrates (470–399 BC), who had a major impact on Western thinking and philosophy. This statement, however, also goes against what is commonly thought about science and scientists. Some consider that science will always have the answers and that scientists know all. Not only is such a belief untrue, it is also potentially dangerous. Thinking flexibly and with an open mind are better traits for a scientist to possess. The history of science and philosophy is littered with theories that at one time were considered to be answers, but were later discarded.

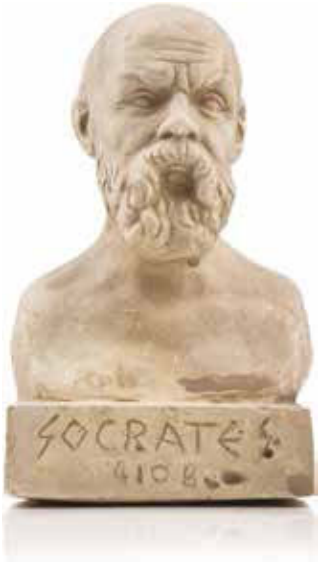

FIGURE 1.2 Socrates, a famous Greek philosopher

In science, it is important that you are not just able to think critically, but also able to think flexibly.

Being able to think critically involves being able to carefully consider information provided to you to help guide decision-making. Thinking flexibly involves being able to consider different points of view.

Science doesn't just involve conducting practical investigations and recording and analysing results. It is important to consider ethics, attitudes, opinions, values and beliefs. Being able to think flexibly and appreciate these different viewpoints is important because it allows you to think in a critical way and strengthen the conclusions you are able to draw.

Being able to think both critically and flexibly has allowed for some of the most exciting and amazing scientific discoveries.

1.2.2 Making judgements

Opinions, values and attitudes involve making **judgements** about the desirability of something, whereas beliefs usually do not. Your **values** may involve making personal judgements and represent a deeper commitment than an attitude would. Values also act as standards in your decision making. **Opinions** can be expressed as a point of view that is based on known facts or available information. Although **beliefs** reflect what we think and know about the world, they do not have to be based on fact.

judgements opinions formed after considering available information

values a deep commitment to a particular issue and serve as standards for decision making

opinions personal views or judgements about something

beliefs feelings or mental acceptance that things are true or real

While you may see the world through the lenses in your eyes, your perceptions are filtered through your beliefs and assumptions.

Other lenses

Your family, cultural and social environments also play a part in how you perceive the world. Your attitudes, values and beliefs may be quite different due to the influence that these factors have on how you shape and organise your understanding of what happens around you. The time that you live in is also important. Imagine the effect this has had on scientists throughout different times in history.

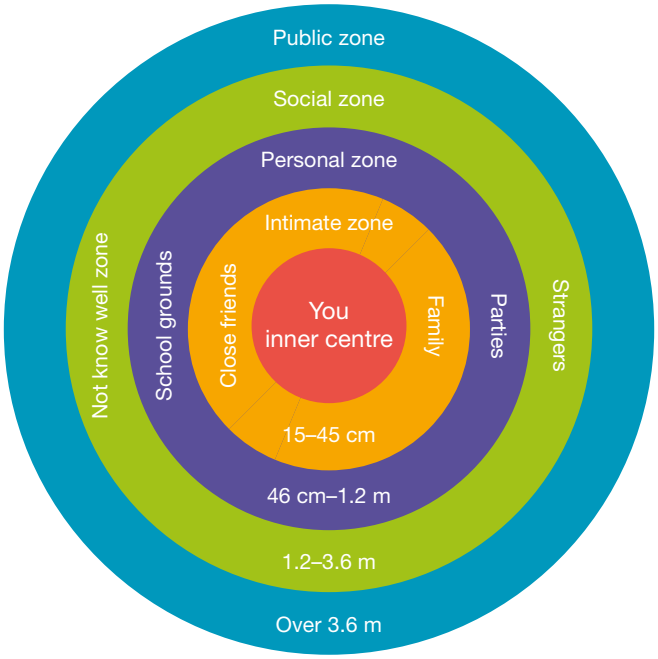

FIGURE 1.3 Proximate rules and the comfortable distance of people in different zones.

Our attitudes can also be expressed by the distance that we place between ourselves and others. **Proximate rules** determine the physical distance (in zones) that is comfortable between people, depending on their relationships (see figure 1.3).

1.2.3 Why do we need to consider attitudes and opinions in science?

What is now considered science may also be described as a branch of philosophy. This branch is involved in trying to explain our observations from both inside and outside our bodies. There are many different ways to analyse the tree of knowledge that we call science. Three of these ways are:

- **inductionism** — suggests that scientific knowledge is proven knowledge and that large amounts of first-hand data, unbiased observations and a structured method can lead to theories that can become universal laws
- **falsification** — the philosopher Karl Popper (1902–1994) believed that no theory was ever proven beyond doubt. He believed that theories were just educated guesses and if they failed rigorous testing they should be thrown out.
- **paradigms** — or ways of thinking. Thomas Kuhn (1922–1996) saw science as being generated by basic theories or groups of ideas that are followed and defended by scientists. These paradigms are accepted even when data suggest that they may not be true. Only when the evidence against the theory becomes too great does the paradigm change, to be replaced by another, until it too is replaced.

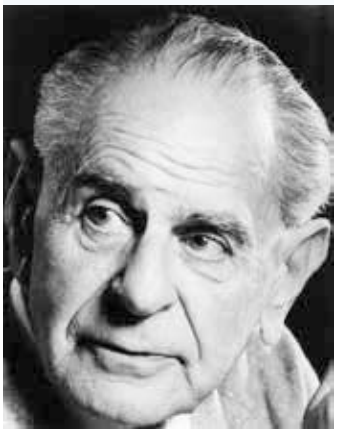

FIGURE 1.4 Karl Popper

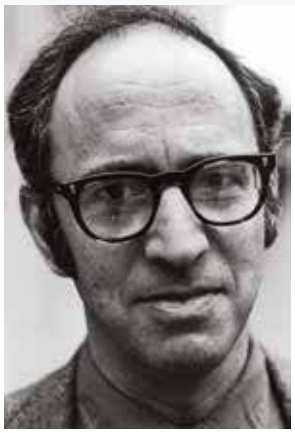

FIGURE 1.5 Thomas Kuhn

proximate rules rules that govern the physical distance that is comfortable between people

inductionism a theory stating that with enough evidence, scientific theories can become universal laws

falsification a credible hypothesis or theory should be able to be tested to be potentially disproved or contradicted by evidence

paradigms generally accepted perspectives, ideas or theories at a particular time

elog-0739

INVESTIGATION 1.1

What are my values and beliefs?

Aim

To reflect on and make decisions regarding a variety of claims

Method

1.

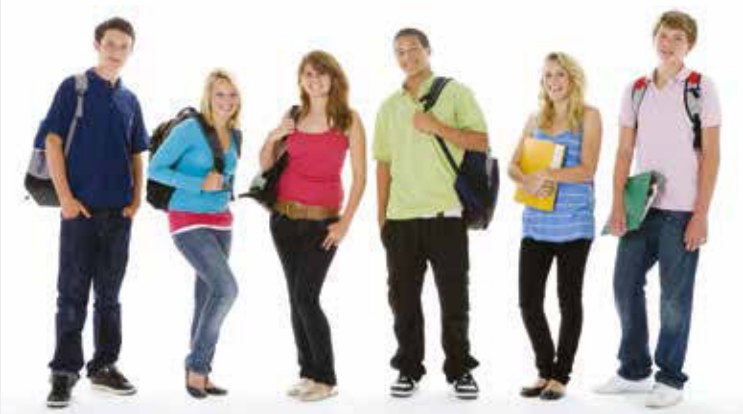

On your own, score each of the following statements on a scale of 0 to 4 where 0 = strongly disagree and 4 = strongly agree.

0	1	2	3	4
Strongly disagree	Disagree	Neutral	Agree	Strongly agree

   a. Books are better than movies.
   b. Fiction is more interesting than non-fiction.
   c. Only wealthy students should get an education.
   d. Science classes should include science fiction stories.
   e. If something is too hard, it's not worth trying.
   f. Students who get below 50 per cent on a test do not deserve an education.
   g. At 15 years of age you have a sense of who you are.
   h. You are weak if you feel the need to belong.
   i. If you failed before, don't bother trying again.
   j. You can have ownership without possession.
2. For three of the statements in step 1, share your opinions by being involved in constructing a class 'opinionogram'.
   a. Divide the classroom into five zones, and assign a score of 0 to 4 to each zone.
   b. Each student now stands in the zone that indicates their score for the first statement.
   c. Discuss the reasons for your opinion with the students in your zone.
   d. Suggest questions that could be used to probe students in different opinion zones.
   e. With students in other zones, discuss their views and share with them the reasons for your opinion.
   f. Reflect on what you have heard from others. Decide if you want to change positions and, if so, change. Give a reason for why you are changing.
   g. Repeat steps (b)–(f) for two other statements.

Results

1. Outline your score for each of the given statements.
2. Construct graphs showing the opinion scales for each statement and comment on any observed patterns.

Discussion

1. a. Reflect on what you have learned about the opinions and perspectives of others.
   b. In your teams, discuss any insightful comments, ideas or opinions.
   c. Suggest questions that could be used to more closely probe reasons for your classmates' opinions. Share these probing questions with your class.

2. Suggest how you have demonstrated resilience, reflectiveness, responsibility and resourcefulness during this activity. Comment on things that you may change if you were to do the activity again.

Conclusion

Summarise your findings about opinions on different values and beliefs.

1.2.4 Communicating attitudes through paralanguage

Attitudes can be communicated both verbally and non-verbally. Rather than just using words, we also use our posture, use of space, gestures, facial expressions, and the tones, inflections, volume and pauses in our speech. The term **paralanguage** is used to describe this non-verbal communication, such as the way that you say something, rather than what you say.

The language of understanding

How can your use of language and non-verbal communication give the right impression about who you are? How do your attitudes affect when, how and why you learn? How can you make your learning and understanding more effective? Part of communication is using appropriate language and understanding what this language means, as shown in figure 1.6.

paralanguage non-verbal parts of communication; for example, the *way* something is said, rather than the words that are used

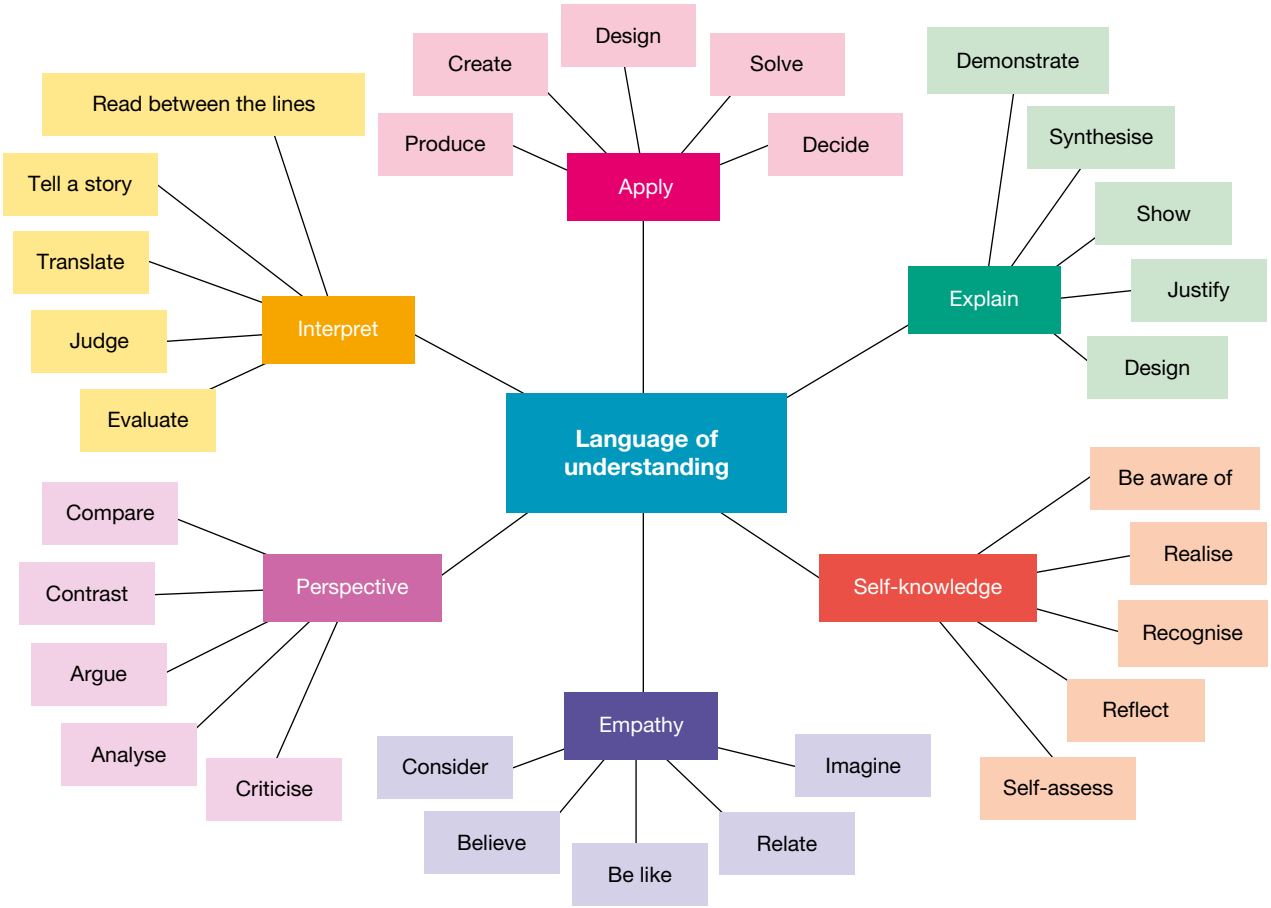

FIGURE 1.6 The language of understanding

Thinking tools

You can organise and communicate your thoughts in many different ways. These thinking tools help you to improve your communication of ideas, organise thoughts, reflect attitudes and display ideas. Some examples include:

- mind maps
- priority grids
- SWOT analysis
- matrices
- cycle maps
- fishbone diagrams.

These thinking tools will be further explored in subtopics through Science Quest 10.

on Resources

eWorkbook Thinking tools and the language of learning (ewbk-6537)

1.2.5 Refinement of theories

What is a theory?

A **theory** is a well-supported explanation of a phenomena, based on investigations, research and observations. In science, theories are often tested using the scientific method.

It is important to note that theories are referred to as well-supported explanations, rather than proven explanations. Theories are formulated based on information available at the time, and provide an explanation of a phenomena.

Theories can change overnight, or take a very long time to change. Theories that were once popular and well accepted may be discarded when too much evidence builds up against them. They are replaced by a theory which better fits the observations.

As our ability to conduct investigations improves over time, our ability to interpret results and make observations is also changing. New technology has allowed us a greater understanding of science than ever before, thereby allowing us to adapt and adjust previously well-supported theories.

However, in 5, 10 or 100 years time, new observations may replace the theories that are currently supported today.

theory a well-supported explanation of a phenomenon based on facts that have been obtained through investigations, research and observations

SCIENCE AS A HUMAN ENDEAVOUR: Refining theories in astrophysics

Until recently, it was accepted that about 23 per cent of our universe was made up of stuff we can't even see. This invisible dark matter is said to lurk in the hearts of galaxies and keep the outermost stars from flying off into the void. It is thought to be responsible for the appearance of clusters of galaxies. But what if this isn't the case?

Newton's theories are again being questioned. A growing number of astrophysicists support a controversial new theory called Modified Newtonian Dynamics (MoND), which has led to some surprising predictions about the evolution of the universe. Previously, galaxies were thought to have formed from relatively dense pockets of matter with dark matter holding them together. The laws of the MoND theory suggest a different picture is possible. If correct, this theory could overthrow the established view of gravity and dark matter. These two areas underpin almost everything known about astronomy. MoND may also lead to a rethinking of Einstein's theory of relativity.

TABLE 1.1 The changing ideas of the universe

Year	Changing idea
1933	Fritz Zwicky coins the term 'dark matter' to describe unseen mass or 'gravitational glue' in galaxy clusters.
1978	Astronomers show that many galaxies are spinning too quickly to hold themselves together unless they are full of dark matter.
1983	Mordehai Milgrom publishes a modified gravity theory called MoND. It explains why galaxies don't fly apart without using dark matter, but remains at odds with Einstein's relativity.
1990s	Studies of galaxies and galaxy clusters show that their gravity bends light more strongly than is expected without dark matter. MoND researchers start devising improved theories to explain extra light bending.
1994	Jacob Bekenstein and Roger Sanders prove that any theory that resolves the light-bending issue and meshes MoND with relativity must involve at least three mathematical fields.
2000	New data on the cosmic microwave background reinforce the standard, dark matter picture of the universe.
2004	Jacob Bekenstein devises a version of MoND that is consistent with relativity.
2005	Constantinos Skordis and others show that relativistic MoND provides a good fit to the microwave background data.

on Resources

Video eLesson Dark matter labs (eles-2688)

CASE STUDY: Newton (1643–1727) and Descartes (1596–1650)

Newton's theory of universal gravitation stated that everything was attracted to everything else. This would mean that the Sun's gravity would keep the Earth and other planets in orbit. Descartes, however, did not think that force could be transmitted through empty space and suggested that the Earth was in some kind of whirlpool that revolved around the Sun.

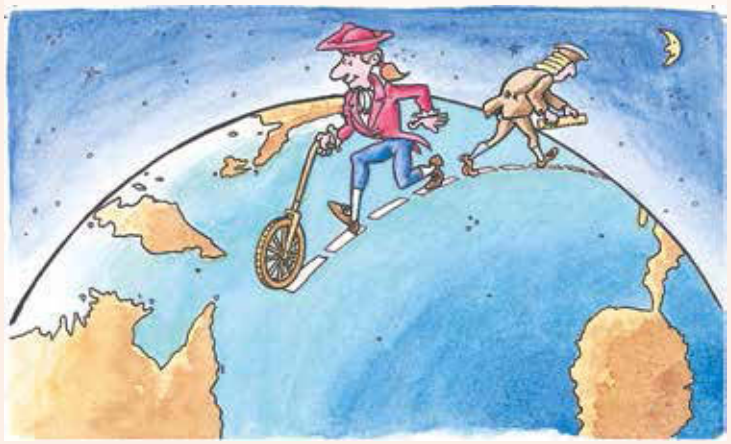

FIGURE 1.7 Newton and Descartes differed in their opinions on gravity and forces.

Another difference between these theories was their predictions about the shape of the Earth. Newton's theory suggested that the Earth would be flatter at the poles and fatter at the equator due to the effects of gravitational force. Descartes' theory suggested the opposite. In 1737, two expeditions left France to travel around the world and measure the curvature of the Earth to resolve the dispute. Upon their return, both expeditions provided measurements that supported Newton's prediction.

ACTIVITY: Exploring the life and times of Newton and Descartes

Find out more about the life and times of Newton and Descartes. Write a newspaper article of the times to describe their rival theories.

How do refinements of existing theories come about?

Theories are refined and adapted for a variety of reasons. This can be through:

- observations made in carefully planned laboratory-based or field-based experiments
- critical reinterpretation of previously accepted facts, producing a new framework
- new technologies that allow for changes to understanding and more depth of knowledge.

SCIENCE AS A HUMAN ENDEAVOUR: Einstein's impact

Albert Einstein's (1879–1955) contribution to modern physics is unique. Over a hundred years ago, when he was only 26 years old, he published a series of original theories that changed the way we see the universe. He published revolutionary ideas on the photoelectric effect, special relativity and Brownian motion.

In his study of Brownian motion, Einstein confirmed the existence of atoms. While other scientists were debating whether light was a particle or a wave, his theory of the photoelectric effect, which described the interaction of light and matter, suggested it was both.

His theory of special relativity examined the nature of space and time. The relativity theory is called 'special' because it doesn't include the effects of gravity. He showed how space and time could mix and match depending on your point of view. Special relativity stated that an atomic clock travelling at high speed in a jet plane ticks more slowly than a stationary clock. His theory also explained how an object could shrink in size and gain mass at the same time. It was this theory that led to the famous equation $E = mc^2$ which links energy and matter. This led to the realisation that huge amounts of energy are released in nuclear reactions. While this has provided some benefits, it has also led to detrimental applications such as the production and use of nuclear weapons.

FIGURE 1.8 A mushroom-shaped cloud is often associated with a nuclear explosion.

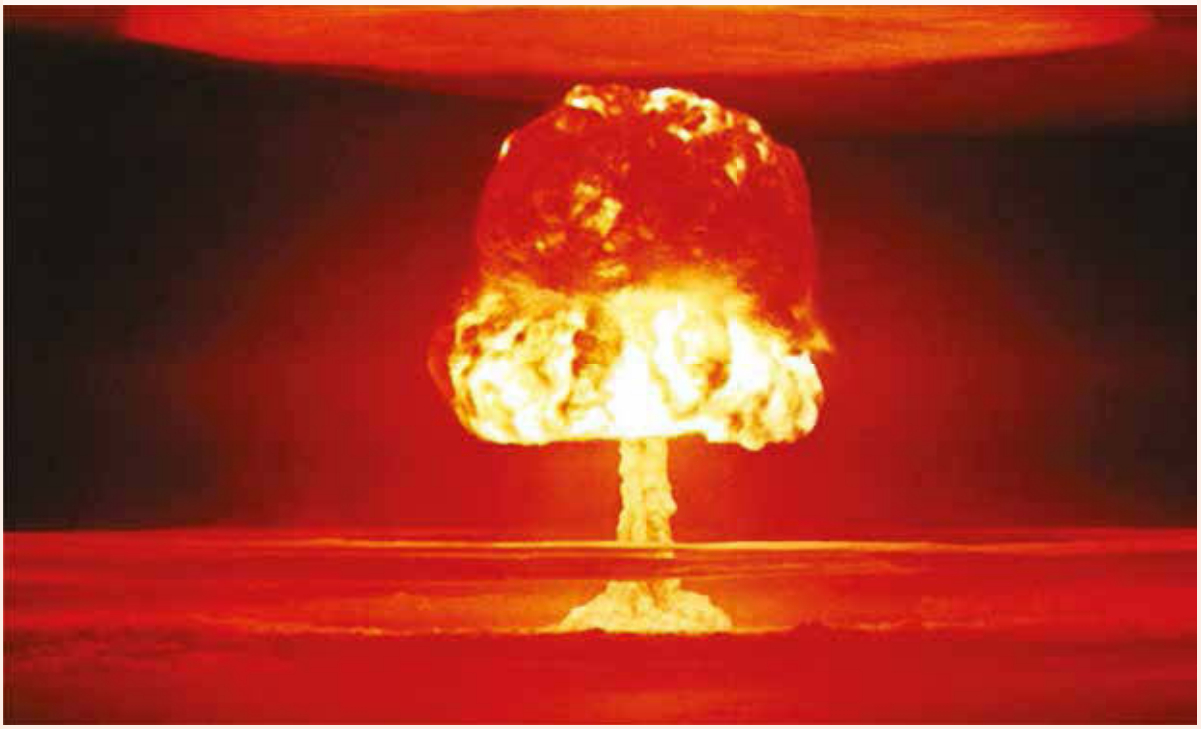

FIGURE 1.9 Einstein's 1939 letter to President Roosevelt

Albert Einstein
Old Grove Rd.
Nassau Point
Peconic, Long Island
August 2nd, 1939

F. D. Roosevelt,
President of the United States,
White House
Washington, D. C.

Sir:

Some recent work by E. Fermi and L. Szilard, which has been communicated to me in manuscript, leads me to expect that the element uranium may be turned into a new and important source of energy in the immediate future. Certain aspects of the situation which has arisen seem to call for watchfulness and, if necessary, quick action on the part of the Administration. I believe therefore that it is my duty to bring to your attention the following facts and recommendations.

In the course of the last four months it has been made probable — through the work of Joliot in France as well as Fermi and Szilard in America — that it may become possible to set up a nuclear chain reaction in a large mass of uranium, by which vast amounts of power and large quantities of new radium-like elements would be generated. Now it appears almost certain that this could be achieved in the immediate future.

This new phenomenon would also lead to the construction of bombs, and it is conceivable — though much less certain — that extremely powerful bombs of a new type may thus be constructed. A single bomb of this type, carried by boat and exploded in a port, might very well destroy the whole port together with some of the surrounding territory. However, such bombs might very well prove to be too heavy for transportation by air.

ACTIVITY: Einstein's letter to President Roosevelt

a. Find out what prompted Einstein to write the letter to President Roosevelt.
b. What were Einstein's thoughts on this application of theories that he had been involved in?
c. If you were in Einstein's situation, suggest how you would feel and what you would do. Present your thoughts in a letter that you would write to a close friend.

1.2.6 Shifting tides

What are the laws of nature? A physical law may be a hypothesis that has been confirmed by experiments so many times that it becomes universally accepted. Current research and advances in technology are increasingly leading some to question the constants or laws that have formed the basis for our science laws (including Einstein's theory of special relativity).

It is good to question what we think we know. Sometimes, the changes in technology and in our attitudes, values and beliefs can alter what we previously thought was a given. Questioning your assumptions can also lead you to deep insights.

on Resources

Video eLessons Theoretical physicists of the twentieth century (eles-2687)
Australia's top scientists (eles-1079)
Hesperides science (eles-1078)

assesson Additional automatically marked question sets

1.2 Exercise

learnON

To answer questions online and to receive **immediate feedback** and **sample responses** for every question, go to your learnON title at www.jacplus.com.au.

Select your pathway

LEVEL 1	LEVEL 2	LEVEL 3
Questions	Questions	Questions
2, 3, 8	1, 4, 6, 9	5, 7, 10

Remember and understand

1. Describe the difference between opinions and beliefs.
2. Fill in the word in the following sentence:
   _____ suggests that scientific knowledge is proven knowledge and that large amounts of first-hand data, unbiased observations and a structured method can lead to theories that can become universal laws.
3. Identify each of the following statements as true or false. Justify your responses.
   a. Attitudes are a combination of feelings, beliefs and actions.
   b. Beliefs involve making judgements about the desirability of something whereas opinions, values and attitudes do not.
   c. Opinions can be expressed as a point of view based on fact whereas beliefs reflect what we think and know about the world, but don't need to be based on fact.
   d. The history of science and philosophy is littered with theories that at one time were considered to be answers, but were later discarded.
   e. Laws in the new theory of Modified Newtonian Dynamics (MoND) could overthrow the established view of gravity and dark matter, question what we currently know about astronomy, and lead to the rethinking of Einstein's theory of relativity.
   f. It can be useful for scientists to question their assumptions.
4. Match the language of learning categories with the appropriate question.

Language of learning	Questions
a. Apply	A. What does this mean?
b. Empathy	B. What are others aware of that I am missing?
c. Explain	C. What are my weaknesses? How do I best learn?
d. Interpret	D. How and where can I use this knowledge?
e. Perspective	E. Is it reasonable? Whose point of view is this?
f. Self-knowledge	F. Why is it so? How does it work?

Apply and analyse

5. A bias is a preference that may inhibit your impartial judgement.
   a. Give an example of how you are biased.
   b. Bias may be revealed by comments that are exaggerations, generalisations, imbalanced opinions stated as facts or emotionally charged words. Look through online articles and select two articles that show examples of bias. Bring these articles to school and discuss the bias with your class.
   c. Suggest why it is important to know your biases.
6. Research one of the following scientists and outline a theory that they have been involved in constructing: Charles Darwin, Michael Faraday, Ernest Rutherford, Jean-Baptiste Lamarck, Francis Crick, Gregor Mendel, Albert Einstein.
7. Research and describe four examples of scientific theories that are no longer in favour.

Evaluate and create

8. Suggest ways in which you can use language positively when you are communicating with others.
9. a.

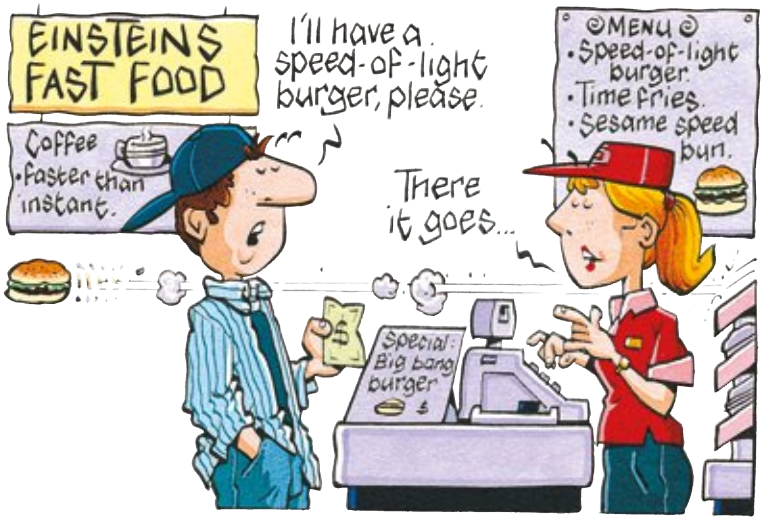

Carefully examine the cartoon shown and then research Einstein's theory of relativity.
   b. On the basis of your findings, explain which ideas the cartoonist is trying to incorporate. Suggest how the cartoon could be improved.

10. Reflect on Einstein's quote 'Imagination is more important than knowledge'. In terms of science, what is your opinion on this statement? Justify your response.

Fully worked solutions and sample responses are available on your digital formats.

1.3 Science and ethics

LEARNING INTENTION

At the end of this subtopic you will be able to explain the influence of ethics in science and describe how this is influenced by goals, rights, needs and duties.

1.3.1 Difficult decisions

If you really wanted something, how far would you go to get it? What wouldn't you do?

If you wanted the lead in the school play, what would you do? Might you take up music lessons or buy the selecting teacher gifts? How about stealing a script so you can get that bit of extra practice in?

1.3.2 Goals, rights, needs and duties

Goals and rights

Shona in figure 1.10 wants to get a place in the school musical. This is Shona's **goal** — it is something she wants to achieve. However, Shona does not have a **right** to a place in the musical; although, as a student of the school, she does have the right to try for a place. A right is something we have if we can expect to be treated in a certain way, no matter what the consequences. A right is different from a need.

goal something that you want to achieve

right something you feel that you are entitled to

Needs and duties

A **need** is something we require. We all have the need to feel we are doing something worthwhile. If Shona gets a place in the musical, she will have a **duty** towards her fellow actors. We often think of having a duty as being required to act in a certain way; for example, telling the truth. Shona may have several duties, such as learning her lines and attending rehearsal sessions.

Needs are often outlined using Maslow's hierarchy of needs, as shown in figure 1.11.

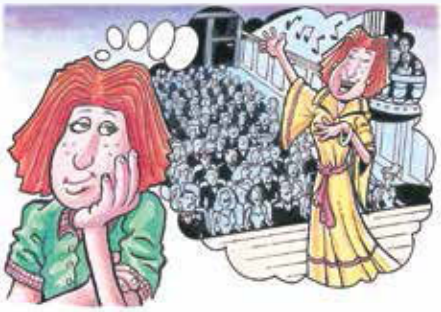

FIGURE 1.10 What are the goals, rights, needs and duties of Shona?

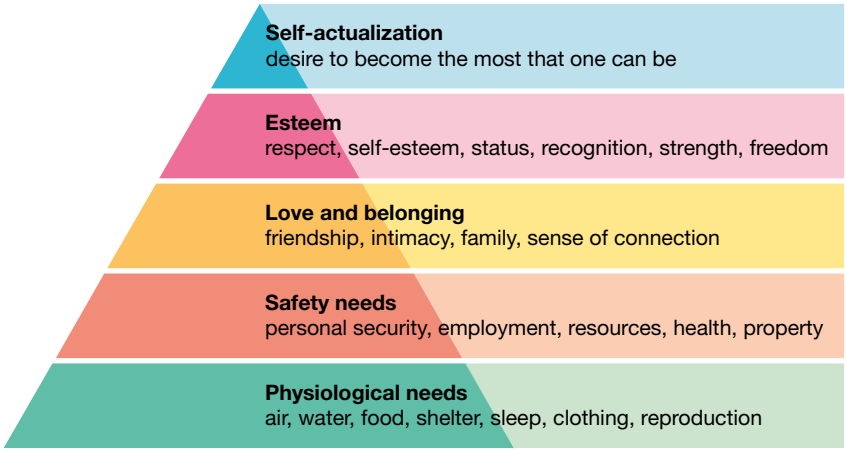

FIGURE 1.11 Maslow's hierarchy of needs

The most important needs are at the base of the hierarchy and are fundamental and primary needs.

Needs are something we require, and are different to wants, which is something we desire.

DISCUSSION

The COVID-19 pandemic brought to light the continual debate between wants and needs, and how opinions around these differ greatly between individuals.

The line between wants and needs often becomes more blurred for individuals in times of crisis, particularly in times of lockdown and economic uncertainty.

Discuss with those around you how and why individuals might view wants and needs differently in times of crisis, and describe four examples of how thoughts on wants and needs differed between individuals during the COVID-19 pandemic.

Duties versus goals

Duties often derive from goals and rights. For example, if you are accused of a crime and appear in court, you have a right to a lawyer, regardless of whether you are innocent or guilty. Your lawyer has a duty to try to get you acquitted — this is your lawyer's goal.

Some situations can become very complicated. For example, a dying man asks his doctor not to keep him alive any longer. Does the doctor have a duty to carry out the man's wishes because of the man's right to decide when and how to die? Or does the doctor have a duty to ignore the man's wishes because of the goal of preserving life?

need something that you require
duty moral obligation or responsibility

How are these related to science?

Scientists are also influenced by goals, rights, needs and duties. A goal of many scientists is to investigate the world around us and attempt to develop explanations of why and how it behaves as it does. Some scientists may also consider this to be their duty or the fulfilment of a need — or even their right to do so!

Science is often used to help us answer questions about how we can apply this knowledge. For example, if we want to know the effect of a particular diet, drug or some other factor on athletic performance, science can provide some answers.

The goals, rights and duties of scientific investigations become less clear when science is asked to provide us with answers about what we should do and how we should behave. **Ethics** are involved in shaping our ideas about what is right and wrong.

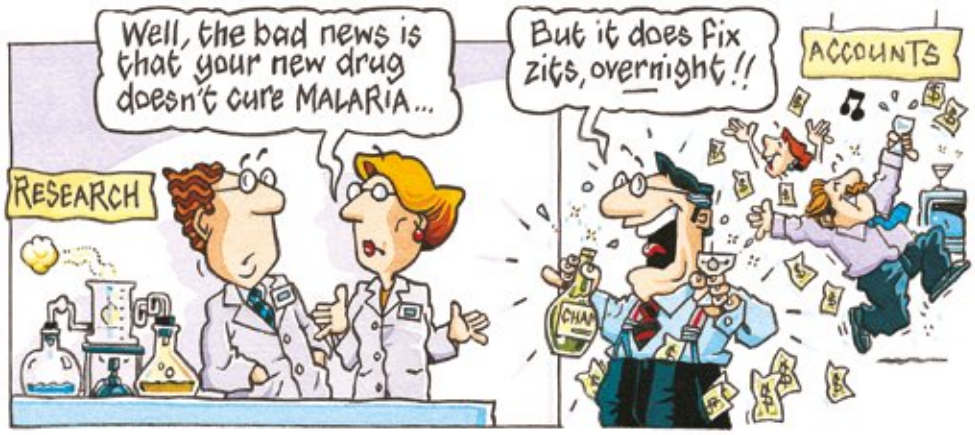

FIGURE 1.12 Should science delve into the mysteries of life? Who decides what will be researched and how discoveries will be used? Is science all about fame and fortune, or is it about seeking the truth? What is your image of science?

1.3.3 Ethics

Ethics involve your moral values. While some ethical values seem to be universal and widely accepted around the world, other ethical values vary — not only between countries, but also between different religions and communities. They may also vary within families, between different generations and throughout different times in history.

A particular scientific investigation or application of technology may be acceptable to one group of people, but highly offensive to another. Different belief systems might give rise to different ethical principles and practices. These may influence the types of scientific investigations performed and the ways in which they are conducted.

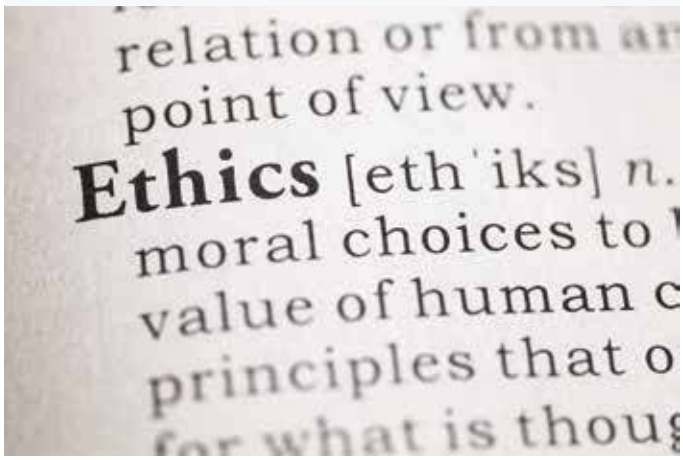

FIGURE 1.13 Ethics are around the idea of moral choice.

Ethical values vary between countries, religions, communities and individuals — even between members of the same family. For example, capital punishment (the execution of a person for committing a crime), is considered by some to be right and by others to be wrong.

ethics the system of moral principles on the basis of which people, communities and nations make decisions about what is right or wrong

Science interacts with ethics in several ways, including:

- affecting the way in which science is conducted
- affecting the types of scientific research carried out
- in the conflict or match between scientific ideas and religious beliefs
- providing scientific community practices that act as a model for ethical behaviour.

The five key principles involved in ethics are:

- Integrity, truthfulness and transparency: honest reporting of any findings.
- Justice: equal access to benefits for various groups and all individuals are treated fairly and equitably.
- Beneficence: maximising benefits to an individual (do more good than harm).
- Non-maleficence: minimising harm caused to individuals.
- Respect and autonomy: valuing living things, both human and non-human, including customs, decision-making and freedom of choice. For living things that cannot make decisions, it ensures they are protected as required. This also includes ensuring that confidentiality is maintained.

It is important to consider ethics in conducting research and investigations. This includes in scientific investigations, medical research and in agriculture.

DISCUSSION

Discuss the following statements with your team.

- Scientists have a responsibility to consider the wider effects of their research.
- Individuals can influence the type of scientific research performed.
- The government controls what is done with scientific research.
- Companies should have total ownership of any research they financially support.

on Resources

eWorkbooks Science and ethics (ewbk-6539)
Difficult decisions (ewbk-6541)

Scientific research and ethics

Scientific research is responsible for discoveries that have been of great value to humankind. A quick glance around us shows lots of products of science that increase our efficiency and improve our lifestyles. Scientific research is also responsible for discoveries that have had negative effects on individuals, communities, countries and our environment.

But when we talk about responsibility, is it science and the discoveries that are responsible, or is it the way in which the knowledge has been used? Who is responsible for how the knowledge is used? These issues are relevant to many examples of current scientific research.

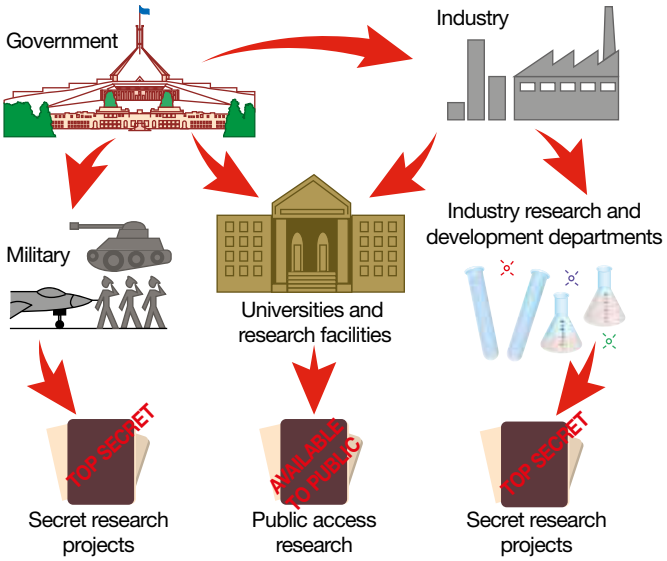

FIGURE 1.14 An example of the movement of money in science

1.3.4 Medical research

Medical research can be driven by need or greed. Sometimes it can provide important information, knowledge and understanding that can not only improve life, but also save it. Sometimes it can achieve this goal as well as make a lot of money for those involved in the research or its funding.

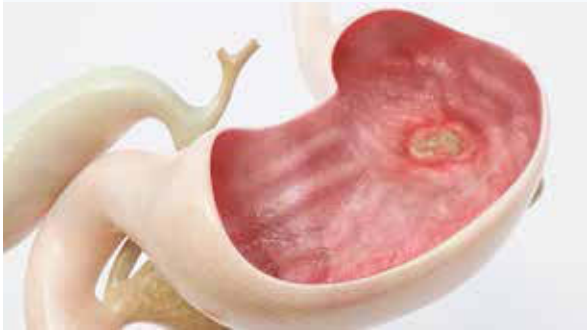

FIGURE 1.15 An illustration of a stomach ulcer

Taking risks

If acid inside your stomach eats into your stomach lining, an ulcer can result. This very painful condition can also cause bleeding and can be difficult to treat. In some cases, surgery is required. It was thought that lifestyle factors, such as spicy food and stress, were key factors that triggered these painful ulcers.

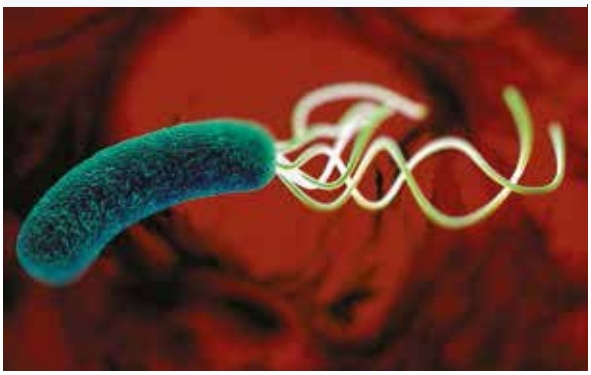

FIGURE 1.16 *Helicobacter pylori* bacteria in the human stomach cause stomach ulcers.

One of the most well known examples of risk taking in research was seen in 2005, when Australian scientists Barry Marshall and Robin Warren received the Nobel Prize in Medicine for their research on stomach ulcers. They showed that the actual cause of many stomach ulcers was not lifestyle, but the presence of the bacteria *Helicobacter pylori*. This revolutionary finding meant that ulcers could be treated with antibiotics.

Their discovery, however, was not recognised for a number of years. Their ideas faced strong opposition from the scientific community. Firm in his conviction that these bacteria were the real cause of ulcers, and that they could be easily cured by antibiotics, Marshall took a drastic step. He drank a container of *Helicobacter pylori* to infect himself! Fortunately for him (and us), although he experienced considerable discomfort, he was cured by antibiotics.

on Resources

Video eLesson *Heliobacter pylori* bacteria (eles-2691)

DISCUSSION

Discuss the following with those around you and share your ideas with the class.

- Were Marshall's actions ethical?
- There are strict regulations on experimentation on humans. Did this give him the right to infect himself?
- Was it his duty?
- Apparently Marshall had carried out a risk assessment and had decided that the benefits of experimenting on himself outweighed the risks involved. Do you agree with his conclusion?
- If you were him, is this what you would have done?

Drug trials

Lots of ethical issues are involved in drug trials and how these types of trials are conducted.

It is important in drug trials that all participants are aware of any risks involved, have full autonomy in the process, and are able to withdraw if they choose.

Often opinions differ in how drug trials should be conducted, such as those outlined in figure 1.17.

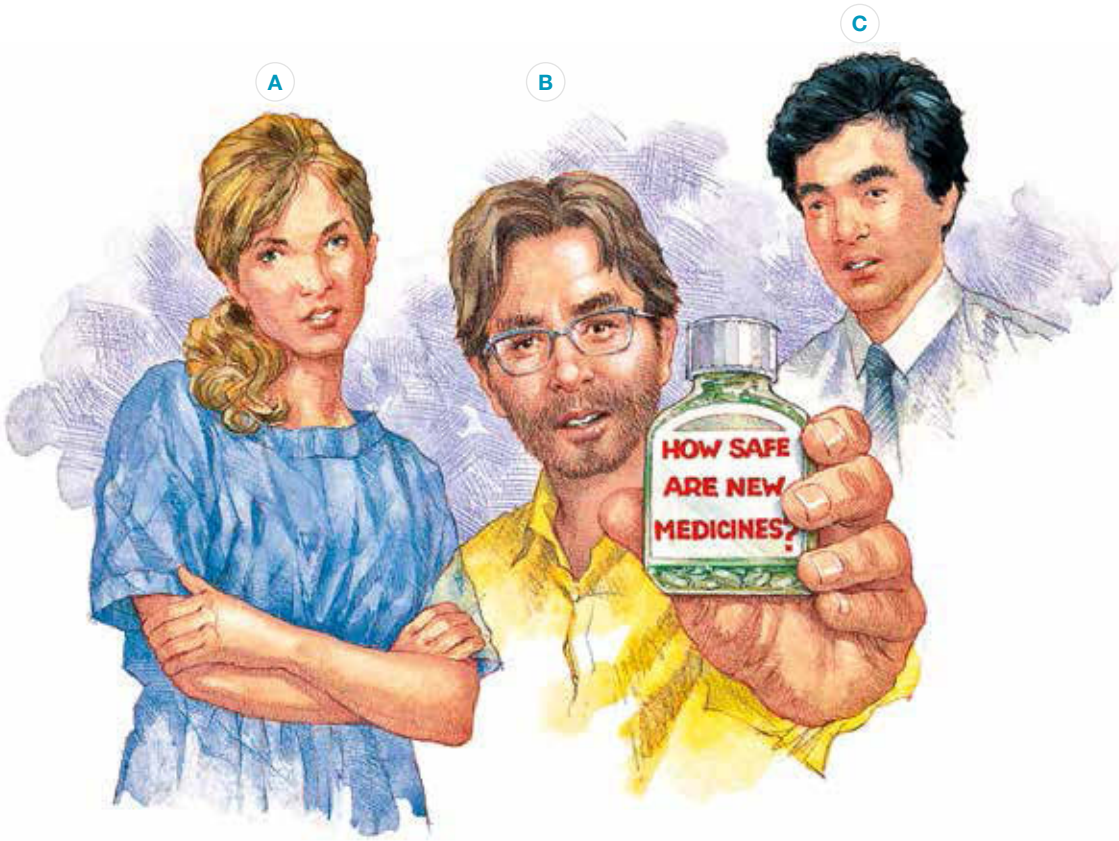

FIGURE 1.17 Different opinions of individuals on drug trials

A The realist

Drug trials are expensive and will add to the cost of the drugs, which is already high.

B The humanist

Testing takes time and we already know that these drugs have been effective. There are people dying who are in need of these drugs now.

C The ethicist

We have a responsibility to test these drugs to ensure that they are completely safe for all members of society. The most rigorous testing should always be carried out.

Sadly, there are many historical cases of drug trials that were not conducted ethically, such as the following.

- During the Tenofovir trials on HIV, individuals were given information in English, when they were French speakers, so were not informed of risks.
- In the Tuskegee syphilis experiments, some individuals were deliberately infected with syphilis and then given **placebos**, despite being informed they were given the treatment.
- During the TGN1412 trials in the United Kingdom, individuals were given anti-inflammatory drugs but were not properly informed of the risks involved.

placebo a medicine or procedure that has no therapeutic effect, used as a control in testing new drugs

CASE STUDY: TGN1412

A new drug, TGN1412, was designed to treat leukaemia and certain autoimmune diseases such as rheumatoid arthritis. In rheumatoid arthritis, the body's immune system turns upon its own tissue and attacks it. The drug TGN1412 is a powerful antibody that works by binding to the immune system's T cells, causing them to activate and multiply rapidly.

TGN1412 made headlines in 2006 after its first trial on human subjects. It was given to six healthy young men in the United Kingdom and caused severe adverse reactions that required intensive care. One man's head swelled to three times its normal size, causing excruciating pain. The worst affected trial volunteer was 20-year-old Ryan Wilson, who was in a coma for three weeks after taking the drug.

Drug trial volunteers are mainly young people, and many are backpackers and students who are attracted to the payments made by pharmaceutical companies. Other controversies have arisen following drug trials in Nigeria and India, where it was unclear whether patients had given their informed consent.

DISCUSSION

How much information should be given to drug trial volunteers? Who should be involved in trialling new drugs? Discuss this and share your thoughts with others.

Applications of medical research

Public institutions, such as universities, carry out medical research to increase our understanding and contribute to the development of possible solutions to current or potential future problems. Some of this research is linked to making money and some purely for the knowledge and understanding that it provides.

Medical research in private companies may also contribute to our knowledge, understanding and problem solving — their key goal, however, is to make a financial profit. The type of research being funded may be influenced more by its money-making potential than by its potential to reduce human suffering and improve quality of life.

CASE STUDY: Ethics around future vaccinations

In the past century, variations of the bird flu virus H5N1 have been responsible for pandemics in which large numbers of humans died. The viruses H1N1 in 1933, H2N2 in 1957 and H3N2 in 1968 preceded the appearance of H5N1 in 1997.

Some articles in the media suggest that the offspring of a modified H5N1 virus may contribute to the end of the human race. Scientists have stated that if there is mixing of the genetic material of the human flu virus with this bird flu virus, it may create something that our immune systems can't fight. In such a situation, millions of people may die. Individual genetic variations may be a key factor in the outcome of who will live and who will not survive.

Our main chance of survival may be the development of a vaccine against a virus that does not yet exist. It is another example of how possible need can direct the journey of scientific discoveries. In this frenzy to create vaccines, many issues arise. How much information should be shared with companies, governments, countries and the public? Will only those who can afford treatment receive it? Is this the new form of natural selection? Who is responsible for taking control and regulating the research and its discoveries?

DISCUSSION

Only about 75 per cent of the world's children are being vaccinated against viruses such as measles, whooping cough and chickenpox. Some new vaccines; for example, against hepatitis and meningitis, have hardly been used at all. If these vaccines can reduce the chance of others becoming ill or dying from particular diseases, who has the responsibility to make sure that they are effectively used? Should the individual take responsibility, or should it be the community, government or scientists?

1.3.5 Animal testing

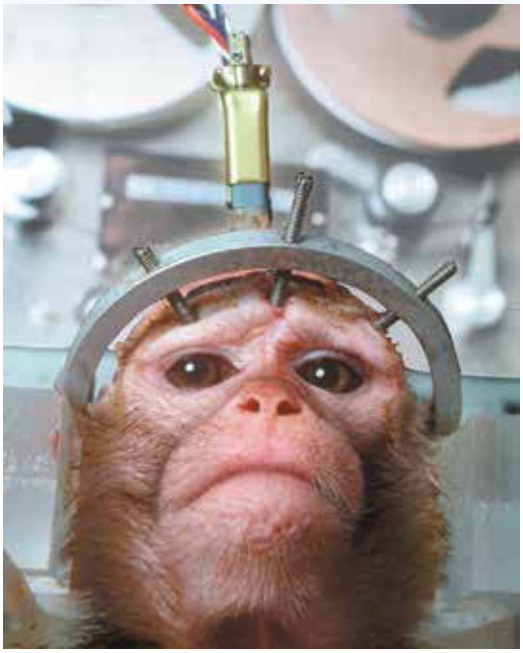

FIGURE 1.18 Animal testing brings up many ethical considerations

Is it ethical to use animals in scientific research, such as that shown in figure 1.18? Animals are used in scientific research to test the effects of cosmetics, different surgical techniques, types of disease treatments, and to find out more about how their and our bodies function. During some of this research animals may experience pain, suffering and even death. There are many ethical issues related to the use of animals in scientific research, the types of animals used and whether the research itself is ethical.

1.3.6 Ethics in agriculture

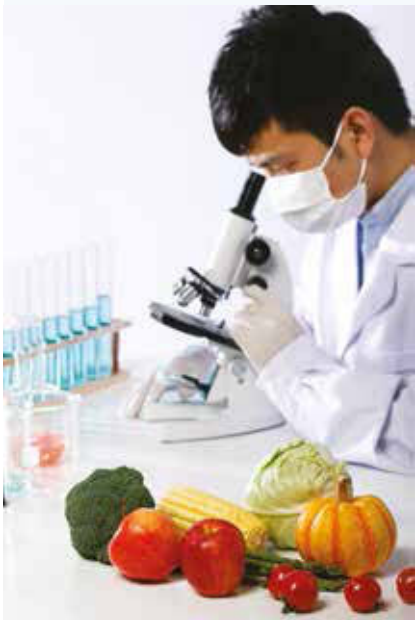

FIGURE 1.19 Genetic modification is used to increase crop yields and quality.

With an increasing global human population comes the need for an increased food supply. Traditional plant breeding methods are being replaced with new technologies. One of these is the use of **genetic modification** (GM). This technology enables plants to be designed with features that increase crop yields and quality.

Some applications of genetic modification enable the development of crops that are resistant to herbicides (for example, canola), can make their own pesticides (for example, cotton) or contain added nutrients (for example, rice).

There is considerable debate about the use of genetic modification because it involves changing the plants at a molecular level: the actual DNA of the plant is modified. This technology can involve moving genes between different species, so the resulting plant is transgenic (contains DNA from different species).

genetic modification the technique of modifying the genome of an organism

DISCUSSION

Discuss the following questions in relation to genetically modified foods in agriculture.

- Is it right to interfere with nature?
- Does the addition of an animal gene to a plant make it suitable for vegetarians?
- Should GM foods show this status on their labels?
- Who should receive the profits?
- Who has ownership of the modified plants?

elog-0741

INVESTIGATION 1.2

Where do I stand on ethical issues in science?

Aim

To reflect on and make decisions regarding a variety of ethical issues in science

Method

1. On your own, score each of the following statements on a scale of 0 to 4, where 0 = strongly disagree and 4 = strongly agree.
   a. Immunisation of children should be compulsory.
   b. Genetic manipulation of food crops and animals should be illegal.
   c. IVF technology should be publicly funded.
   d. Nuclear reactors should be built in each Australian state and territory.
   e. Cosmetics should be tested on other animals prior to their availability to humans.
   f. The development of new drugs should be done by non-profit organisations rather than those that may make a profit.
   g. If an effective but expensive drug is available to cure a life-threatening disease, it should be available to everyone, not just those who can afford it.
   h. Genetically modified food should be clearly labelled as such.
   i. Close relatives of humans, such as monkeys and chimpanzees, should not be used as animals in scientific research that tests the effectiveness of treatments against various diseases.
   j. Scientists should be allowed to experiment on themselves.
2. For at least three of the statements, share your opinions by being involved in constructing a class 'opinionogram'.
   a. Divide the classroom into five zones, and assign a score of 0 to 4 to each zone.
   b. Each student should stand in the zone that indicates their score for the first statement.
   c. Have a member of the class record the number of students at each point of the scale.
   d. Discuss the reasons for your opinion with the students in your zone.
   e. Suggest questions that could be used to probe students in different opinion zones.
   f. Share reasons for your opinion with students in other zones and listen to their reasons for their stance.
   g. Reflect on what you have heard from others. Decide if you want to change positions and, if so, change. Give a reason for why you are changing.
   h. Have a member of the class record the number of students at each point of the scale.
   i. Repeat steps (b)–(h) for the other two statements.
   j. Reflect on what you have learned about the opinions and perspectives of others.
   k. Suggest questions that could be used to more closely probe reasons for your classmates' opinions. Share these probing questions with your class.

Results

1. Outline your score for each of the given statements.
2. Construct graphs showing the opinion scales for each statement and comment on any observed patterns.
3. Construct a PMI chart for each statement based on opinions and statements made by others in the class.

Discussion

1. Research two of the issues above. Construct a table with reasons for and against. Compare and discuss your table with others.
2. Select one of the statements (ensure it is different from the statements debated in step 2 of the Method) and organise a class debate.

Conclusion

Summarise your findings about opinions on ethical issues in science.

on Resources

assesson Additional automatically marked question sets

1.3 Exercise

learnON

To answer questions online and to receive **immediate feedback** and **sample responses** for every question, go to your learnON title at www.jacplus.com.au.

Select your pathway

LEVEL 1	LEVEL 2	LEVEL 3
Questions 1, 2, 6	Questions 3, 5, 8	Questions 4, 7, 9

Remember and understand

1. Identify each of the following statements as true or false. Justify your responses.
   a. A right is something we have if we can expect to be treated in a certain way, no matter what the consequences.
   b. Scientists can be influenced by goals, rights, needs and duties.
   c. The goals, rights and duties of scientific investigations become clearer when science is asked to provide us with answers about what we should do and how we should behave.
   d. Ethics are often involved in shaping our ideas about what is right and wrong.
   e. The type of research being funded by some private companies may be influenced more by its money-making potential than by its potential to reduce human suffering and improve quality of life.
   f. Nobel prize recipient Barry Marshall drank a container of *Helicobacter pylori* to infect himself to support his conviction that the actual cause of many stomach ulcers was bacterial rather than lifestyle.
2. Outline the five main principles of ethics.
3. Describe some ethical issues related to animal testing.
4. Outline some of the arguments against using genetically modified crops.

Apply and analyse

5. a. Laura is a member of the pre-musical performance squad. Shona would like to be a member of the squad.
   Think about this situation and the goals, rights, needs and duties that Laura and Shona each have, and then copy and complete the following table.

TABLE Identifying and specifying goals, rights, needs and duties

Person	Goals	Rights	Needs	Duties
Laura				
Shona				
Teacher in charge of casting				
Audience for the musical				
Rest of the cast				

   b. How people behave in any situation is largely determined by how they perceive the relative importance of their goals, rights, needs and duties.
      i. Describe how Shona may behave if she perceives that her goals and needs are of greater importance than those of others.
      ii. Contrast this with the behaviour you may expect if she perceives her goals as being less important than those of others.
      iii. How do you think Laura and Shona should behave towards each other?
6. Analyse each of the levels in Maslow's hierarchy of needs. How does this apply to your everyday life?
7. Drug trials were conducted in 2020 to test a vaccine against COVID-19. Provide recommendations on how integrity, justice, beneficence, non-maleficence and autonomy can be assured.

Evaluate and create

8. Comment on the following statement: 'Scientific discoveries should belong to everyone'. Outline your opinions of this and write three paragraphs justifying your response.
9. We have had to face some very complex and difficult issues because of recent scientific and technological advances. Examples of issues being faced in Australia include:
   - compulsory immunisation of children
   - genetic manipulation of food crops and animals to optimise such things as their resistance to pests and their growth rate
   - irradiating food to maximise its shelf life
   - public funding of IVF technology
   - reducing irrigation to improve water quality of rivers
   - building a new nuclear reactor in Australia.

   Research one of the preceding issues and create a report summarising ethical considerations around this.

Fully worked solutions and sample responses are available on your digital formats.

1.4 Designing and conducting your own investigation

LEARNING INTENTION

At the end of this subtopic you will be able to design and conduct investigations with attention to variables, reports and scientific processes.

1.4.1 The scientific method

As a science student you are required to undertake scientific investigations. These investigations will not only help you understand scientific concepts, they can be a lot of fun! Scientists around the world all follow what is known as the **scientific method**. This allows scientists to examine each other's work and build on the scientific knowledge gained. An important aspect of science is being able to reproduce someone else's experiment. The more evidence a scientist has about a theory, the more accepted the theory will be.

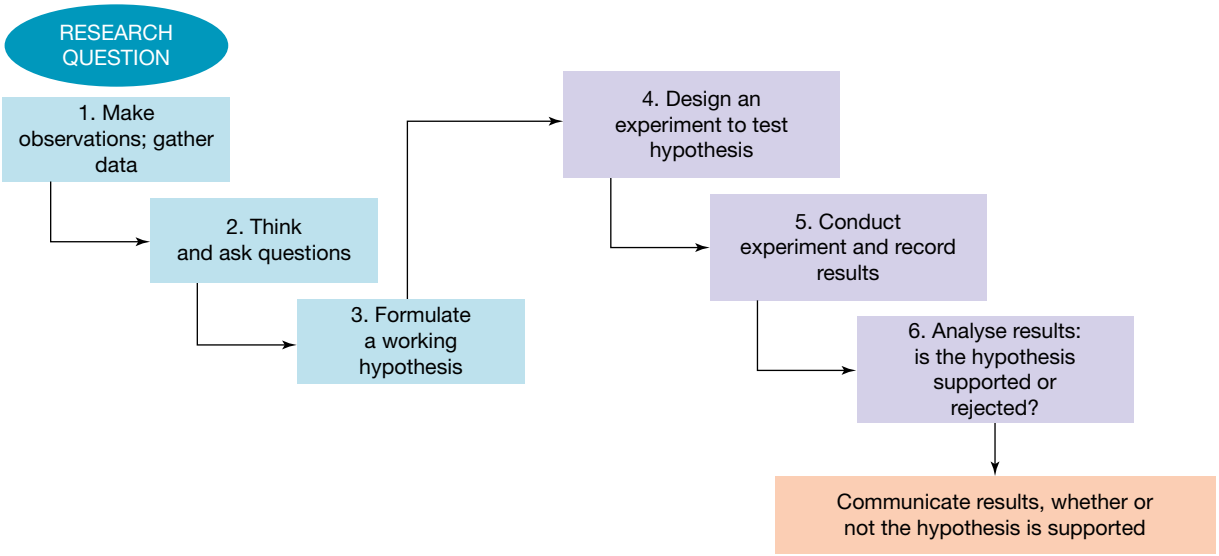

FIGURE 1.20 The scientific method

The scientific method is summarised in figure 1.20.

The skills you will develop in conducting scientific investigations include the following:
- questioning and predicting
- planning and conducting
- recording and processing
- analysing and evaluating
- communicating scientifically.

1.4.2 Begin with a plan

Whenever you take a trip away from home, you need to plan ahead and have some idea of where you are going. You need to know how you are going to get there, what you need to pack and have some idea of what you are going to do when you get there.

It's the same with an experimental investigation. Planning ahead increases your chances of success. It's easier if you can break an investigation down into steps.

scientific method a systematic approach to planning, undertaking research, and analysing data and observations

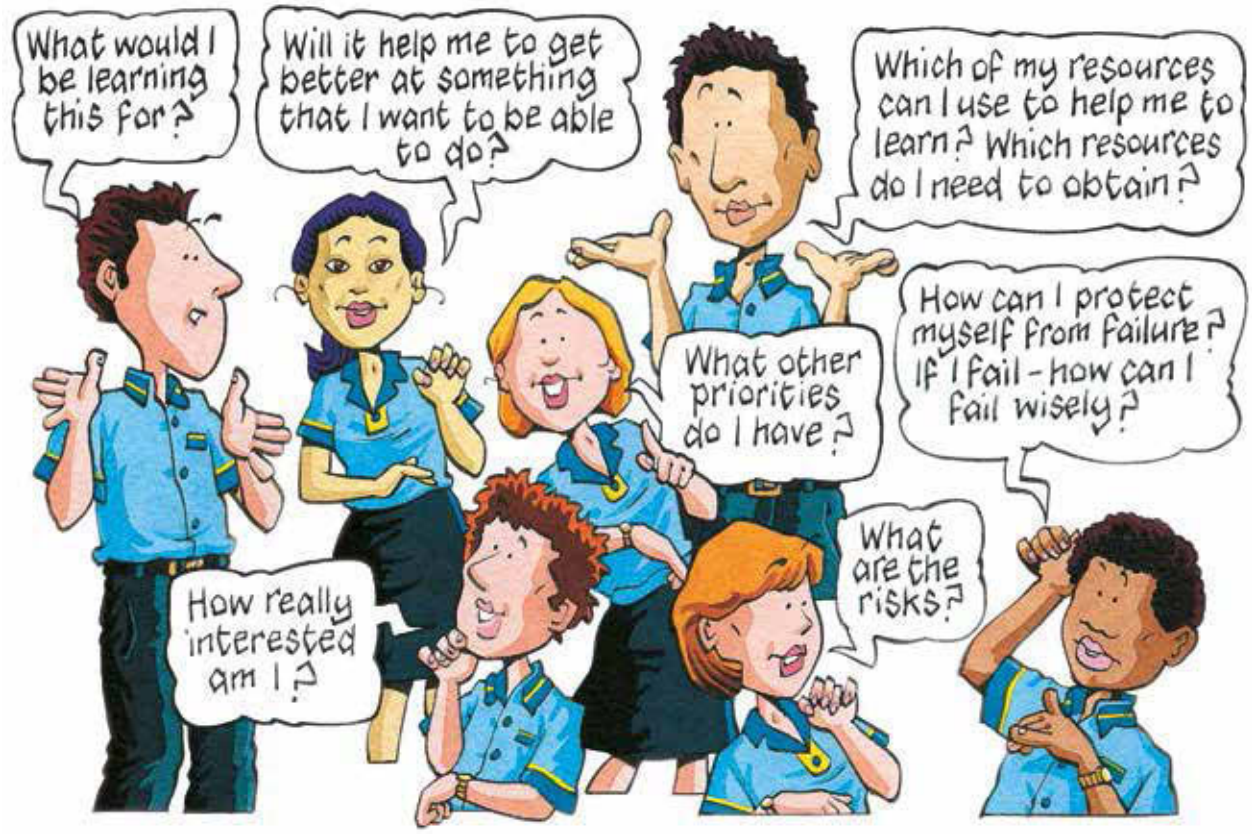

FIGURE 1.21 What sorts of questions do you ask yourself to decide whether you should take on new learning?

Designing your own investigation requires a great appreciation of your learning, and requires you to be creative, organised and be able to persevere and adapt when things don't work the way you expect.

Part of being a scientist is through the action of refinement — there are no failures in science, but, instead, lessons that allow you to adjust your hypothesis and try something new. That is all part of the excitement of scientific investigation.

The four Rs

In order to plan an investigation, it helps to consider the four Rs: resilience, reflectiveness, responsibility and resourcefulness.

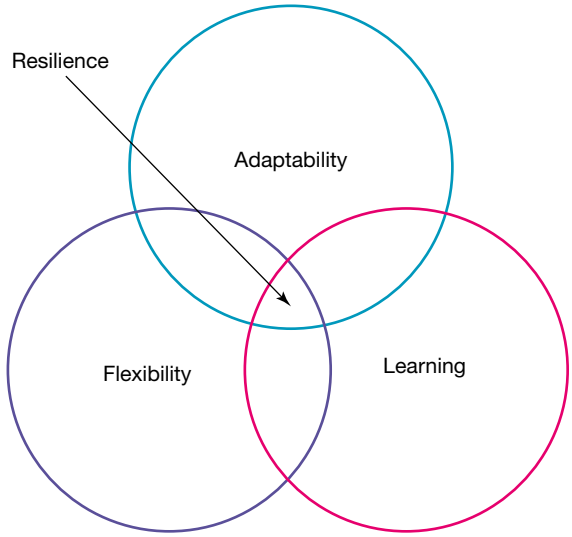

FIGURE 1.22 Resilience involves many different aspects

- **Resilience** is about believing in yourself and having the ability to tolerate sometimes feeling a little uncomfortable. As learning is an emotional business, your ability to tolerate emotions is important. Learning is not always fast and smooth; there can be frustrating flat spots, exhilarating highs and upsetting setbacks. Resilience helps you to stick with it and recover from any disappointments. It is important in learning to help you tolerate your emotional seesaw. The components of resilience are shown in figure 1.22.
- **Reflectiveness** is being self-aware and mindful of what could be and what has been. It involves being open-minded and sometimes standing back and looking at the big picture; asking yourself if your own assumptions are getting in the way of the truth.
- **Responsibility** is being able to manage yourself and your learning. It's about monitoring your progress and thinking about other options and different perspectives.
- **Resourcefulness** is knowing what tools you have and when to use them. It's about taking responsible risks and using a range of appropriate learning tools and strategies.

1.4.3 Keeping records

A **logbook** is an essential part of a long scientific investigation. It provides you with a complete record of your investigation, from the time you begin to search for a topic. Your logbook will make the task of writing your report very much easier.

A logbook is just like a diary. Make an entry whenever you spend time on your investigation. Each entry should be clearly dated. It's likely that the first entry will be a mind map or list of possible topics. Other entries might include:

- notes on background research conducted in the library. Include all the details you will need for the bibliography of your report (see section 1.4.10)
- a record of the people that you asked for advice (including your teacher), and their suggestions
- diagrams of equipment, and other evidence that you have planned your experiments carefully
- all of your 'raw' results, in table form where appropriate
- an outline of any problems encountered and how you solved them
- first drafts of your reports, including your thoughts about your conclusions

An online logbook

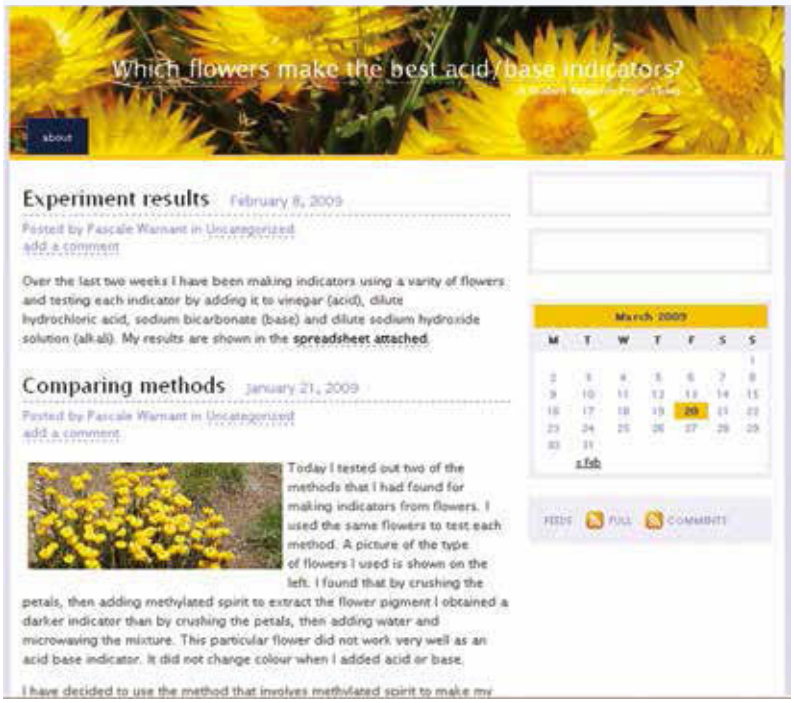

FIGURE 1.23 A blog used as a logbook for a student research investigation.

An exercise book can be used as a logbook, but there are several advantages in maintaining your logbook online in the form of a **blog** or in a program such as OneNote. If you choose to use a blog to record your investigation, there are many sites that will allow you to set up a free blog. Your teacher might be able to provide some suggestions.

resilience the ability to tolerate feeling a little uncomfortable sometimes

reflectiveness being self-aware, open-minded and sometimes standing back and looking at the big picture

responsibility being able to manage yourself and your learning

resourcefulness taking responsible risks and using a range of appropriate learning tools and strategies

logbook a complete record of an investigation from the time a search for a topic is started

blog a personal website or web page where an individual can upload documents, diagrams, photos and short videos

Once you set up a blog, every entry you make will be dated automatically. You can upload documents, diagrams, photos and short videos. You can also add links to other sites and invite friends, family and teachers to post comments about your progress.

You should take some precautions if you decide to use a blog as a logbook.

- Limit your posts to those related to your science investigation. Don't use your logbook blog for social networking.
- Do not include your address or phone number.
- If your blog is on the internet (rather than a school intranet):
  - do not post any photos of yourself in school uniform or any other clothing that will identify where you go to school
  - do not include your full name, address, phone number or the name of your school in the blog; use only your first name or a nickname
  - use privacy settings or use a password to ensure that only trusted school friends, family and your teacher have access to the blog.

on Resources

eWorkbook Setting up a logbook (ewbk-6543)

1.4.4 Finding a topic

Your investigation is much more likely to be of high quality if you choose a topic that you will enjoy working on. These steps might help you choose a good topic.

1. Think about your interests and hobbies. They might give you some ideas about investigation topics.
2. Make a list of your ideas.
3. Brainstorm ideas with a partner or in a small group. You might find that exchanging ideas with others is very helpful.
4. Find out what other students have investigated in the past. Although you will not want to cover exactly the same topics, investigations performed by others might help you to think of other ideas.
5. Do a quick search in the library or at home for books or newspaper articles about topics that interest you. Search the internet. You might also find articles of interest in magazines or journals. You could use a table (such as table 1.2) to organise your ideas.

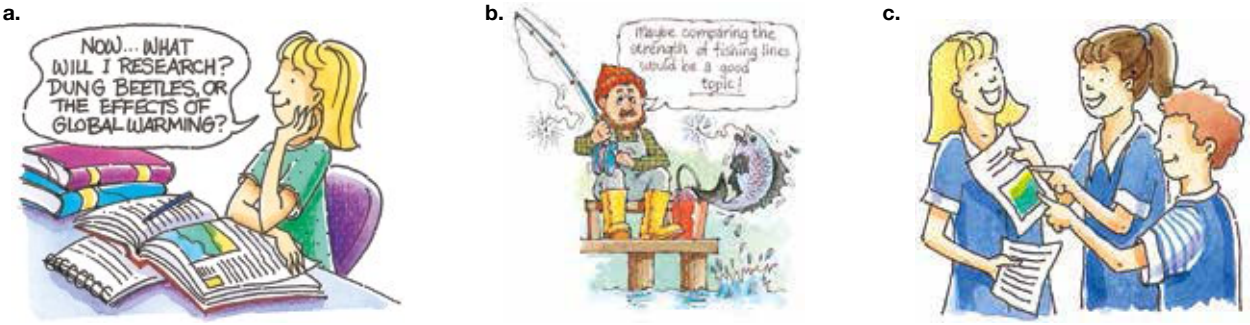

FIGURE 1.24 When designing a research question it helps to **a.** think about your interests, **b.** think about your hobbies and **c.** brainstorm your ideas with others.

TABLE 1.2 A record of topic area and relevant resources

Topic area	Name of book, magazine, website, etc.	Chapter or article	Topic ideas

From observations to ideas

Many ideas for scientific investigations start with a simple observation. Some well-known investigations and inventions from the past started that way.

Even discoveries that were made by accident (such as the discovery of penicillin by Fleming) would not have been made without observation skills.

Other important 'ingredients' in these discoveries are curiosity and the ability to ask questions and form ideas that can be tested by experiment and further observation.

DISCUSSION

Write a list of things you are curious about (you may look around the room to help you) — this may be something you observe around you or even something related to one of your hobbies. Discuss this with the class and see if you can come up with a list of ideas for an investigation.

1.4.5 Formulating a question

Once you have decided on your topic, you need to determine exactly what you want to investigate. It is better to start with a simple, very specific question than a complicated or broad question.

For example, the topic 'basketball' is very broad. Many simple questions could be asked about basketball that you could use as a basis of an investigation.

- What size basketball bounces the highest?
- What angle should you throw the ball from the free throw line to shoot a goal?
- What surface of basketball court allows you to run the fastest?

Your question needs to be realistic and testable. In defining the question, you need to consider whether:

- you can obtain the background information that you need
- the equipment that you need is available
- the investigation can be completed in the time you have available
- the question is safe to investigate.

In science, it is important that you continually revise and refine your investigation question. You may find that your question is too broad and doesn't provide clear observations or findings that allow you to draw conclusions. You may find that your question cannot be answered through investigation or observations that are available to you. You might even find that when designing your investigation, you do not have the time and resources to answer your investigation question. It is important that as you formulate questions, you keep track of the refinement and revision of this question. It is often helpful to record a note to yourself about WHY you altered your question of investigation.

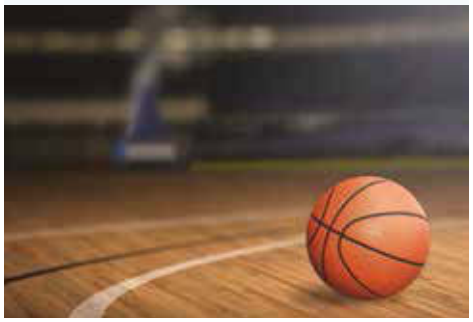

FIGURE 1.25 What questions might you ask about the topic of basketball?

1.4.6 Creating an aim and hypothesis using variables

What are variables?

In every investigation, there are different variables. Variables are observations or measurements that can change during an experiment. You should only change one variable at a time in an experiment.

When determining your aim and hypothesis, you need to be able to identify your independent and dependent variable.

The **independent variable** is the one which is deliberately manipulated by an investigator during an experiment (what is being tested).

The **dependent variable** is the one that is measured or observed by the investigator during an experiment. It is a variable that may change when the independent variable is changed.

For example, if you were performing an experiment to find out which brand of fertiliser was best for growing a particular plant, the independent variable would be the brand of fertiliser. The dependent variable would be the heights of the plants after a chosen number of days.

A third type of variable, known as **controlled variables**, are also important in designing investigations. These will be explored in section 1.4.7.

Aim

Your investigation should have a clear and realistic aim. Your aim should be very specific and related to your variables. The aim of an investigation is its purpose, or the reason for doing it.

When writing an aim, you should always link together the dependent and independent variables. Some examples of aims are as follows.

- To determine how the size of wheels affects the speed of a toy car
- To compare the effect of different fertilisers on the growth of pea plants
- To find out whether different coloured lights affect the growth of algae in an aquarium
- To determine which metal is the most reactive in hydrochloric acid

independent variable a variable that is deliberately changed during an experiment

dependent variable a variable that you measure that can be influenced by changes to the independent variable

controlled variables the conditions that must be kept the same throughout an experiment

Hypothesis

A hypothesis is a statement that is a prediction for your investigation. Your hypothesis should relate to your aim and should be testable with an experimental investigation.

The results of your investigation will either support (agree with) or not support (disagree with) the hypothesis. A hypothesis cannot be proven correct, but rather have evidence that further supports the statement made.

There are many ways to formulate a hypothesis. It is important that it is a statement and not a question.

One way to write a hypothesis is through the IF…THEN… format. Some examples of hypotheses (based on the earlier aims) are:

- IF the wheels of a toy car are increased in size, THEN the speed of the car will increase
- IF the fertiliser with the most nutrients is used, THEN the pea plants will grow at a faster rate
- IF different lights are shone on algae in an aquarium, THEN algae under the red light will have the highest growth rate
- IF different metals are placed in hydrochloric acid, THEN group I metals will be the most reactive and produce the most hydrogen gas

1.4.7 Designing an experiment

In order to complete a successful investigation, you need to make sure that your experiments are well designed. Once you've decided exactly what you are going to investigate, you need to be aware of:

- which variables need to be controlled and which variables can be changed
- whether a control is necessary
- what observations and measurements you will make and what equipment you will need to make them
- the importance of repeating experiments (replication) to make your results more reliable
- how you will record and **analyse** your data.

A poorly designed investigation is likely to produce a conclusion that is not valid.

Controlling variables

When you are testing the effect of an independent variable on a dependent variable, all other variables should be kept constant. Such variables are called controlled variables. For example, in the fertiliser experiment, the type of plant, amount of water provided to each plant, soil type, amount of light, temperature and pot size are all controlled variables. The process of controlling variables is also known as **fair testing**.

analyse examine methodically and in detail to answer a question or solve a problem

fair testing a method for determining an answer to a problem without favouring any particular outcome

control an experimental set-up in which the independent variable is not applied

valid sound or true experiment that can be supported by other scientific investigations

The need for a control

Some experiments require a **control**. A control is needed in the fertiliser experiment to ensure that the result is due to the fertilisers and not something else. The control in this experiment would be a pot of plants to which no fertiliser was added. All other variables would be the same as for the other three pots.

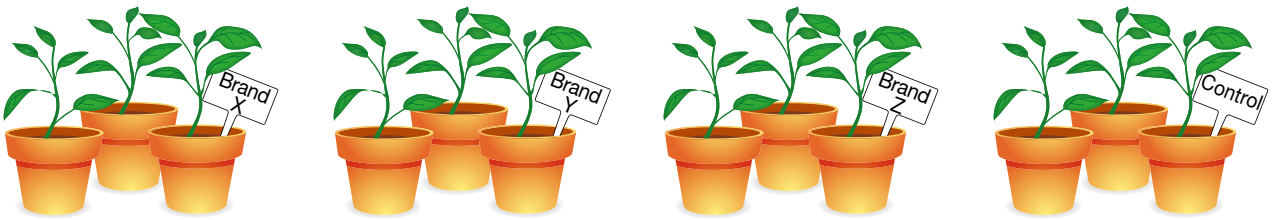

FIGURE 1.26 It is important that you include a control group that does not have the independent variable applied to it.

Valid experiments

A **valid** experiment gathers data on what it actually set out to measure. If your aim was to find out whether watering plants with sea water affects their growth rate, comparing the number of radish seeds that germinate after one week when watered with tap water or sea water would not be a valid method because it does not actually measure growth rate. It tests the effect of sea water on seed germination.

Reliable experiments

Replication is the repeating of an experiment to make sure you have collected **reliable data**. In the case of the fertiliser experiment, a more reliable result could be obtained by setting up multiple pots for each brand of or having multiple seedlings in each pot. An average result for each brand or the control could then be calculated.

A reliable experiment provides consistent results when repeated, even if it is repeated on different days and under slightly different conditions; for example, in a different room or with a different researcher collecting the data. Replication increases the reliability of an experiment. This can involve simply doing the same experiment a few times, or having different groups repeat the same experiment and pooling the data gathered by each group when writing the report.

on Resources

eWorkbook Variables and controls (ewbk-6545)

Video eLesson A good experiment? (eles-2630)

1.4.8 Getting approval

You should now be ready to write a plan for your investigation. You should not commence any experiments until your plan has been approved by your science teacher. You plan should include:

1. **Title**
   The likely title — you may decide to change it before your work is completed. Usually, your title is your research question. The title should be in the form of a question; for example, How does watering grass seeds with a detergent solution affect their growth?
2. **The problem**
   A statement of the question that you intend to answer. Include a hypothesis. A hypothesis is an educated guess about the outcome of your experiments. It is usually based on observations and able to be tested by further observations or measurements.
3. **Outline of your experiment**
   Outline how you intend to go about answering the question. This should briefly outline the experiments that you intend to conduct.
4. **Equipment**
   List here any equipment that you think will be needed for your experiments.
5. **Resources**
   List here the sources of information that you have already used and those that you intend to use. This list should include library resources, organisations and people.

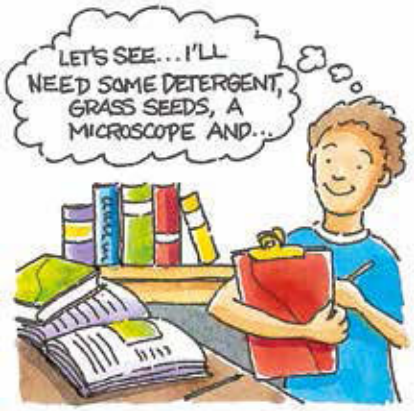

FIGURE 1.27 Write out a plan for your investigation.

replication repeating of an experiment to make sure you have collected reliable data

reliable data consistent data that is achieved when an investigation is replicated

Safety

When getting approval from your teacher, it is important to show that you have considered safety (and ethics, which was covered earlier in the topic).

Some general safety precautions that will help to ensure you and others are not harmed include:

- Wearing protective clothing. This might include laboratory coat, safety glasses and gloves.
- Being aware of the position of safety equipment, such as fire blanket, fire extinguisher, safety shower and eye wash.

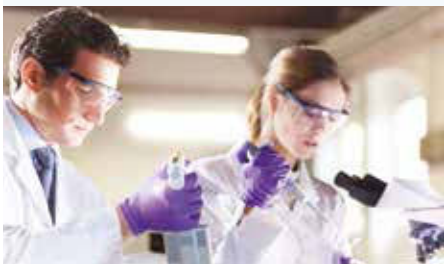

FIGURE 1.28 Safety equipment is vital in various experiments.

- Reading labels carefully to confirm contents and concentration of chemicals or pathogenic agents.
- Correct disposal of equipment and chemicals, including damaged equipment (i.e. broken glassware) and cleaning and packing up of equipment.
- Conducting an investigation as outlined in your approved plan. Don't vary your plan without approval from your teacher.

Often, hazards are addressed through a **risk assessment**, which allows for the identification of hazardous chemicals and equipment, the risks involved and what procedures need to be followed to work safely with these. You may be asked to create a risk assessment by your teacher as part of the submission of your plan.

1.4.9 Conducting investigations and gathering data

Once your plan has been approved by your teacher, you may begin your experiments.

Details of how you conducted your experiments should be recorded in your logbook. All observations and measurements should be recorded. Use tables where possible to record your data.

Where appropriate, measurements should be repeated and an average value determined. All measurements — not just the averages — should be recorded in your logbook.

Photographs should be taken if appropriate.

You might need to change your experiments if you get results you don't expect. Any major changes should be checked with your teacher.

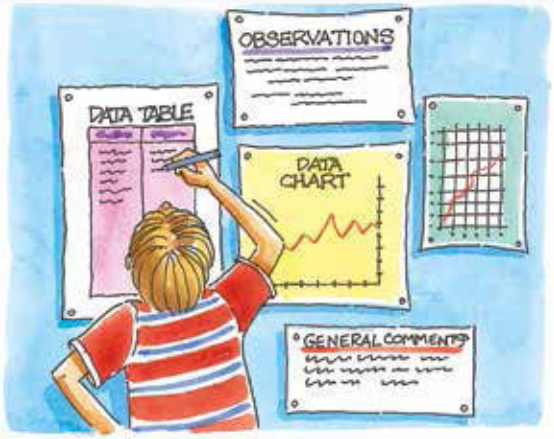

FIGURE 1.29 All observations and measurements should be recorded.

Precision and accuracy

As you plan and carry out your investigation you need to ensure that the data you collect is **precise** and **accurate**. Choosing the most appropriate instruments to make your measurements is important.

- Precision refers to how close multiple measurements of the same investigation are to each other.
- Accuracy refers to how close an experimental measurement is to a known value.

If an archer is precise, their arrows hit close to one another. If an archer is accurate, their arrows hit close to the target.

risk assessment a procedure that identifies the potential hazards of an experiment and gives protective measures to minimise the risk

precise multiple measurements of the same investigation being close to each other

accurate an experimental measurement that is close to a known value

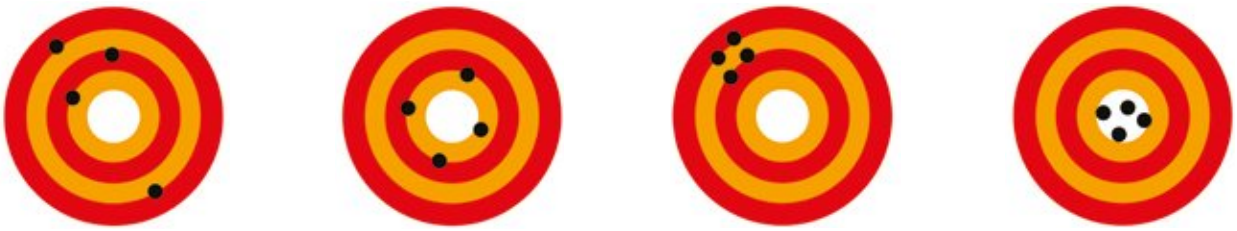

FIGURE 1.30 Comparing accuracy and precision

Not accurate not precise | Accurate but not precise | Not accurate but precise | Accurate and precise

Choosing equipment for precision

Choosing the correct piece of equipment is critical to ensure that your results are precise. Your bathroom scales and the electronic scales in a science laboratory both measure mass, but the laboratory scales are more precise. Your school might have different sets of scales that measure to one or two decimal places. Scales that measure to two decimal places are more precise. High precision scales are needed for some of the senior chemistry experiments.

For measuring instruments with a scale, such as thermometers, rulers and measuring cylinders, the graduations (lines) on the scale give an indication of the precision of the instrument. Generally, an instrument with smaller gradations is more precise.

When liquids are placed in a vessel, the surface of the liquid is often curved (as shown in figure 1.31). This curved surface of a column of liquid is called a **meniscus**. Measurements must be recorded from the bottom of this meniscus.

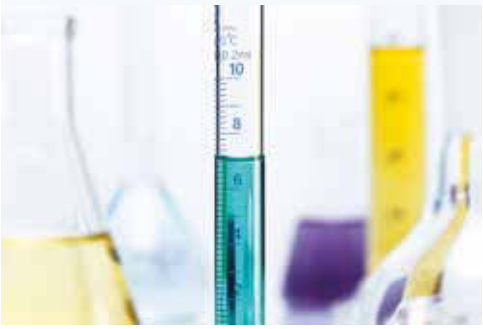

FIGURE 1.31 You always should measuring liquids from the base of the meniscus

Ensuring equipment is accurate

Measurements can be very precise, but incorrect. Every so often current affairs TV programs bring attention to service stations that overcharge customers for petrol by having faulty petrol pumps that give inaccurate readings of the amount of petrol delivered by the pump. For each litre of petrol pumped, the machine might give a reading of 1.1 L and the customer is charged accordingly. The machine is quite precise, but not accurate.

Some measuring instruments require **calibration** to ensure that they provide accurate measurements. The calibration might be part of the manufacturing process, or it may need to be carried out by the user regularly. A pH meter is a device that needs to be calibrated regularly. pH is a measure of the acidity of a substance. You can measure pH with a universal indicator.

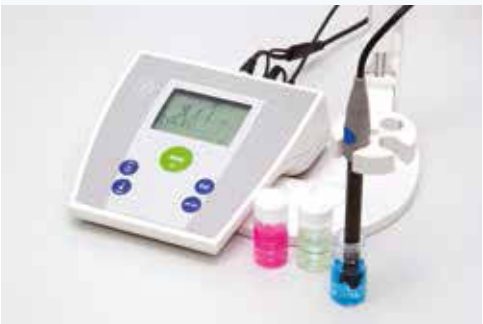

FIGURE 1.32 A pH meter needs to be calibrated regularly to ensure it gives accurate readings.

For a more precise reading a pH meter can be used. It is a device that is placed in the solution and it gives a reading of the pH to one or two decimal places. Over time it can lose its calibration and give inaccurate readings. A reading of 6.25 might be displayed when the solution actually has a pH of 5.38. To calibrate the pH meter you place it in solutions of known pH and adjust the device until it reads the correct values for these solutions. You can then use the meter to measure the pH of a solution with an unknown concentration.

1.4.10 Graphing variables

Many different types of data can be collected in scientific experiments. Data is often presented in tables or as graphs.

Tables

Tables can be used to record data to help separate and organise your information. All tables should:

- have a heading
- display the data clearly, with the independent variable in the first column and the dependent variable in later columns
- include units in the column headings and not with every data point
- be designed to be easy to read.

meniscus the curve seen at the top of a liquid in response to its container

calibration the process whereby a measuring instrument is restored to accuracy

TABLE 1.3 The effect of different brands of fertilisers on the height of seedlings.

Fertiliser	Height of seedling (cm)				
	Day 2	Day 4	Day 6	Day 7	Day 8
Brand X	2	3	5	6	9
Brand Y	3	5	7	9	11
Brand Z	1	2	3	5	7
Control	0	0.6	1.8	2.5	4

Graphs

Graphs can help you see patterns and trends in your data. Once your data is recorded in a table, you need to work out the best graph to choose. This is often affected by the type of data you have (is your data qualitative or quantitative).

If you use a graph to show your results, you would normally graph the independent variable (the one you changed) on the *x*-axis, and the dependent variable (the one you measured) on the *y*-axis. When the dependent variable changes with time, you can graph time on the *x*-axis and the dependent variable on the *y*-axis. For example, in the fertiliser experiment, two types of graphs could be used, a line graph or a column graph (bar chart).

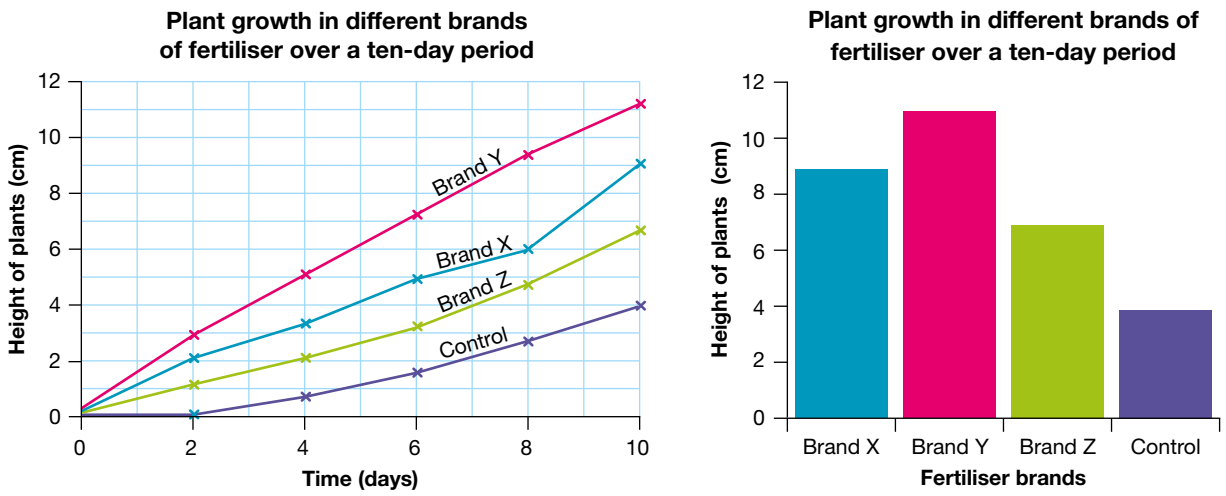

FIGURE 1.33 Some examples of graphs used in a fertiliser experiment

Different types of graphs are appropriate in different circumstances.

- *Scatterplots* require both sets of data to be numerical. Each dot represents one observation. A scatterplot can easily show trends between data sets, and correlations can be seen. A line of best fit may be added to show the overall trend in the data.
- *Bar/column* graphs can be used when one piece of data is qualitative and the other is quantitative. The bars are separated from each other. The horizontal axis has no scale because it simply shows categories. The vertical axis has a scale showing the units of measurement.
- *Histograms* are a special kind of bar graph that show continuous categories, and are often used when examining frequency. The bars are not separated.
- *Pie charts* and *divided bar charts* are used to show frequencies or portions of a whole. This includes percentages or fractions.

on Resources

eWorkbook Organising and evaluating results (ewbk-6547)

Interactivity Pie graphs (int-4061)

1.4.11 Writing your report

You can begin writing your report as soon as you have planned your investigation, but it cannot be completed until your observations are complete. Your report should be typed or neatly written on A4 paper and presented in a folder. It should begin with a table of contents, and the pages should be numbered. Your report should include the following headings (unless they are inappropriate for your investigation).

Scientific report structure

Abstract

The abstract provides the reader with a brief summary of your whole investigation. Even though this appears at the beginning of your report, it is best not to write it until after you have completed the rest of your report.

Introduction

Present all relevant background information. Include a statement of the problem that you are investigating, saying why it is relevant or important. You could also explain why you became interested in the topic.

Aim

State the purpose of your investigation; that is, what you are trying to find out. Include the hypothesis.

Materials and methods

Describe in detail how you did your experiments. Begin with a list or description of equipment that you used. You could also include photographs of your equipment if appropriate. The method description must be detailed enough to allow somebody else to repeat your experiments. It should also convince the reader that your investigation is well controlled. Labelled diagrams can be used to make your description clear. Using a step-by-step outline makes your method easier to follow.

Results

Observations and measurements (often referred to as data) are presented here. Data should, wherever possible, be presented in table form for ease of reading. Graphs can be used to help you and the reader interpret data. Each table and graph should have a title. Make sure you use the most appropriate type of graph for your data.

Your results should allow for trends and patterns to be seen, and for any outliers (unusual results) to be observed.

When showing your results, you should consider the mean (average), median (middle values) and range to help best show your data, and which type of data will best reflect your findings.

Discussion

Discuss your results here. Begin with a statement of what your results indicate about the answer to your question. Explain how your results might be useful. Any weaknesses in your design or difficulties in measuring could be outlined here. Explain how you could have improved your experiments. What further experiments are suggested by your results?

You should also outline how error has affected your results. Errors may include:

- **Human error** — mistakes made by individuals. These may be a major miscalculation in your results or a significant misreading or misinterpretation of results (for example, the indicator turned green and you accidentally note down it was red). Human errors impact the reliability of your data, as it is very difficult for similar results to be obtained by other individuals if you made a mistake and drew incorrect conclusions based off this.
- **Systematic error** — errors that affect accuracy (how close a measurement is to the actual value). This is often due to equipment error; for example, a 30 cm ruler is actually only 29 cm, so all measurements are wrong using this ruler.

- **Random error** — chance errors that may occur that affect how close results are to each other (precision). These are often mitigated by repeating investigations and taking an average. These are normal errors that occur; for example, slight differences in reaction time when recording the time taken for a reaction to occur. **Parallax errors** are random errors caused by reading scales from a different angle or position.

As well as the above , you should also address any uncertainties in the data that you obtain, and factors that may influence the accuracy and precision of your data and findings.

In your discussion, you may also link your information to similar findings or other scientific reports. In using secondary data, you should ensure that this is valid, and from a source that is reliable, such as in peer-reviewed scientific journals.

You may use this secondary scientific evidence alongside your primary data that you gathered to help support your findings. Remember, there may be multiple explanations for your data, so secondary sources can assist you in formulating conclusions.

Conclusion

This is a brief statement of what you found out. It is a good idea to read your aim again before you write your conclusion. Your conclusion should also state whether your hypothesis was supported. You should not be disappointed if it is not supported. In fact, some scientists deliberately set out to reject hypotheses!

Bibliography

Make a list of books, other printed or audio-visual material and websites to which you have referred. The list should include enough detail to allow the source of information to be easily found by the reader. Arrange the sources in alphabetical order.

The way a resource is listed depends on whether it is a book, magazine (or journal) or website. For each resource, list the following information in the order shown:

- author(s), if known (book, magazine or website)
- title of book or article, or name of website
- volume number or issue (magazine)
- URL (website) and the date you accessed the web page
- publisher (book or magazine), if not in title
- place of publication, if given (book)
- year of publication (book, magazine or website)
- chapter or pages used (book).

Some examples of different sources are listed below:

- Taylor, N, Stubbs A., Stokes, R. (2020) *Jacaranda Chemistry 2 VCE Units 3 & 4*. 2nd edition. Milton: John Wiley & Sons.
- Gregg, J, (2014), 'How Smart are Dolphins?' *Focus Science and Technology*, Issue 264, February 2014, BBC, pages 52–57
- Australian Marine Wildlife Research & Rescue Organisation, http://www.amwrro.org.au, 2014.

Acknowledgements

List the people and organisations who gave you help or advice. You should state how each person or organisation assisted you.

on Resources

eWorkbook Components of a practical report (ewbk-6549)

assesson Additional automatically marked question sets

human error mistakes made by the person performing the investigation

systematic error an error (often due to equipment) that affects the accuracy of results

random error an error that affects the precision of results

parallax error the effect where the position or direction of an object appears to differ when viewed from a different position

1.4 Exercise

learnON

To answer questions online and to receive **immediate feedback** and **sample responses** for every question, go to your learnON title at www.jacplus.com.au.

Select your pathway

LEVEL 1	LEVEL 2	LEVEL 3
Questions	Questions	Questions
1, 3, 5, 9	2, 4, 6, 11	7, 8, 10

Remember and understand

1. Construct a flowchart to show the steps that you need to take before beginning your experiments.
2. What is the advantage of repeating an experiment several times?
3. Describe the difference between an independent and a dependent variable. Provide an example of each.
4. Outline an example of the use of a control in an experiment.
5. In which section of your report do you describe possible improvements to your experiments?

Apply and analyse

6. For each problem described, identify the independent and dependent variable and three other variables that would need to be controlled.
   a. Josie wanted to find out whether adding salt to a pot of water causes it to boil faster.
   b. Charlotte would like to investigate if plants watered with pure water grow faster than those watered with lemonade.
   c. Jayden is testing the hypothesis that wearing a swimming cap makes you swim faster.
   d. Shinji is testing the myth that classical music played to a baby in the womb results in them having a higher IQ.
   e. Nikita has heard that most people shrink slightly (in height) throughout the day and stretch out at night. She would like to know whether this is true.
7. Discuss the advantages and disadvantages of using a blog as a logbook for your investigation.
8. Why is it better to write the abstract of a scientific report last, even though it appears at the beginning?
9. Describe why it is important to write a risk assessment before you conduct an investigation.

Evaluate and create

10. You wish to conduct a practical investigation to determine how fast 100 mL water takes to boil in different sized containers.
    a. Write a research question for this topic.
    b. Write an aim and hypothesis for this investigation.
    c. Summarise the materials you would use in this investigation.
    d. Write a method summarising how you will explore this topic.
11. A student explored the growth of a plant when watered with different solutions and obtained the following results.
    Show this information in a graph and analyse the data obtained.

TABLE The effect of watering plants with different types of solutions on plant growth

Watering solution	Growth of plant (cm)		
	Day 1	Day 2	Day 3
Water	2.1	5.4	7.1
Lemonade	3.2	6.7	9.4
Soda water	2.5	5.9	8.2

Fully worked solutions and sample responses are available on your digital formats.

1.5 SkillBuilder — Controlled, dependent and independent variables

online only

Why do we need to manage variables in an investigation?

In an investigation, it is important to only change one of the variables at a time and then observe what that change brings about in the other variables.

Select your learnON format to access:

- an overview of the skill and its application in science (Tell me)
- a video and a step-by-step process to explain the skill (Show me)
- an activity and interactivity for you to practise the skill (Let me do it)
- questions to consolidate your understanding of the skill.

on Resources

Video eLesson	Controlled, dependent and independent variables (eles-4156)
Interactivity	Controlled, dependent and independent variables (int-8090)
eWorkbook	SkillBuilder — Controlled, dependent and independent variables (ewbk-4630)

1.6 SkillBuilder — Writing an aim and forming a hypothesis

online only

Why do we need to write aims and form hypotheses?

In science, we conduct investigations to draw conclusions and gather data and results. Every investigation requires an aim — a short statement of what we are trying to achieve. Alongside an aim, the ability to formulate predictions is important in science. This is performed through the use of a hypothesis. Being able to write aims and hypotheses are vital skills for any scientist.

Select your learnON format to access:

- an overview of the skill and its application in science (Tell me)
- a video and a step-by-step process to explain the skill (Show me)
- an activity and interactivity for you to practise the skill (Let me do it)
- questions to consolidate your understanding of the skill.

on Resources

Video eLesson	Writing an aim and forming a hypothesis (eles-4155)
Interactivity	Writing an aim and forming a hypothesis (int-8089)
eWorkbook	SkillBuilder — Writing an aim and forming a hypothesis (ewbk-4626)

1.7 SkillBuilder — Measuring and reading scales

online only

Why do we need to measure and read scales?

When conducting experiments, it is critical that measurements and data are recorded accurately. Whether measuring volume or temperature, or interpreting alternate scales, it is important that they are recorded accurately.

In science, a scale or set of numbered markings generally accompanies each measuring device. For example, your ruler measures length, and its scale has markings enabling you to measure with an accuracy of 0.1 cm. When reading a scale, it is important to determine what each of the markings on the scale represents.

A small measuring cylinder can provide a reasonably precise measurement of a volume of water but, if it is not read at eye level, the measurement may not be accurate. Measurements should always be made with your eye in line with the reading you are taking. When scales are read from a different angle, the reading is not accurate. This type of reading error is called parallax error.

Select your learnON format to access:

- an overview of the skill and its application in science (Tell me)
- a video and a step-by-step process to explain the skill (Show me)
- an activity and interactivity for you to practise the skill (Let me do it)
- questions to consolidate your understanding of the skill.

on Resources

Video eLesson	Measuring and reading scales (eles-4153)
Interactivity	SkillBuilder — Measuring and reading scales (int-0201)
eWorkbook	SkillBuilder — Measuring and reading scales (ewbk-4620)

1.8 SkillBuilder — Creating a simple column or bar graph

online only

What is a column or bar graph?

Column graphs show information or data in columns. In a bar graph, the bars are drawn horizontally and in column graphs, they are drawn vertically. They can be hand drawn or constructed using computer spreadsheets.

Select your learnON format to access:

- an overview of the skill and its application in science (Tell me)
- a video and a step-by-step process to explain the skill (Show me)
- an activity and interactivity for you to practise the skill (Let me do it)
- questions to consolidate your understanding of the skill.

on Resources

Video eLesson	Creating a simple column or bar graph (eles-1639)
Interactivity	SkillBuilder — Creating a simple column graph (int-3135)
eWorkbook	SkillBuilder — Creating a simple column or bar graph (ewbk-4636)

1.9 SkillBuilder — Drawing a line graph

online only

What is a line graph?

A line graph displays information as a series of points on a graph that are joined to form a line. Line graphs are very useful to show change over time. They can show a single set of data, or they can show multiple sets, which enables us to compare similarities and differences between two sets of data at a glance.

Select your learnON format to access:

- an overview of the skill and its application in science (Tell me)
- a video and a step-by-step process to explain the skill (Show me)
- an activity and interactivity for you to practise the skill (Let me do it)
- questions to consolidate your understanding of the skill.

on Resources

Video eLesson	Drawing a line graph (eles-1635)
Interactivity	SkillBuilder — Drawing a line graph (int-3131)
eWorkbook	SkillBuilder — Drawing a line graph (ewbk-4638)

1.10 Sample scientific investigation

LEARNING INTENTION

At the end of this subtopic you will be able to design your own investigation using a sample investigation as an example.

1.10.1 Investigating muddy water

Sean, a Year 10 student, conducted an experimental investigation to compare the turbidity (cloudiness) of water in the following three locations:

- a creek near his school
- a creek near his home
- a river near his home.

His search for information in the library revealed that the cloudiness was caused by particles of soil (and sometimes pollution) suspended in the water. Sean chose his topic because he was interested in the environment. He felt that clean water was the right of all living things. His research and background knowledge led him to form the hypothesis that 'the clearest water will be in the river'.

Sean took water samples from each of the three locations on four days. He found a method of measuring turbidity from a library book. It involved adding a chemical called potash alum to a sample of water in a jar. The potash alum makes the particles of suspended soil clump together and fall to the bottom of the jar. A layer of mud is formed. The height of the mud at the bottom is then measured.

A summary of Sean's method, including a list of materials and equipment required, is shown. You will notice that Sean used a fourth sample. It was needed as a control and contained distilled water. This was to ensure that there was nothing in the pure water to cause a layer at the bottom of the jar when the potash alum was added. His results are in table 1.4.

SEAN'S INVESTIGATION

Materials

- 4 large jars or bottles with lids for collecting water samples (capacity of about 1 L each)
- 4 identical jam jars with lids, labelled 1, 2, 3 and 4
- metal teaspoon (not plastic, in case it breaks)
- potash alum (potassium aluminium sulfate)
- 4 water samples from different locations
- ruler with 1-millimetre graduations
- 100 mL measuring cylinder
- permanent marker

Method

1. Water samples (about 1 litre each) were collected from a specific part of the creeks and river on the same day.
2. Each of three clean jars was filled to the same level with the water samples — a labelled jar for each location. A fourth labelled jar was filled to the same level with distilled water.
3. One level teaspoon of potash alum was added to each jar. Lids were put on the jars and the jars were shaken.
4. The jars were left for 30 minutes to allow the particles to settle.
5. The height of the layer of mud on the bottom of each jar was measured and recorded.
6. The jars were emptied and washed and the experiment was repeated three more times.
7. Water samples were collected from the same locations on three other days over a ten-day period and the entire experiment was repeated three more times.

TABLE 1.4 Results table measuring the levels of mud in water samples from three different areas

Water sample	Height of mud (mm)															
	Day 1				Day 2				Day 3				Day 4			
	Test			Average	Test			Average	Test			Average	Test			Average
	1	2	3		1	2	3		1	2	3		1	2	3	
1. Home creek	3.5	4.0	5.0	4.2	5.0	4.5	5.0	4.8	4.5	5.0	4.5	4.3	5.0	4.5	4.0	4.5
2. School creek	2.5	2.0	2.0	2.2	3.0	2.5	2.5	2.7	2.0	2.5	2.5	2.3	2.0	2.0	2.5	2.2
3. Barnes River	1.0	0.5	0.0	0.5	2.0	1.0	1.5	1.5	0.5	1.0	0.5	0.7	0.5	0.5	0.5	0.5
4. Distilled water	0.0	0.0	0.0	0.0	0.0	0.0	0.0	0.0	0.0	0.0	0.0	0.0	0.0	0.0	0.0	0.0

1.10.2 Analysing the data

Sometimes it is necessary to refine the raw data (the data initially collected), presenting them in a different way. Sean was planning to use his average measurements to make a column graph. He decided to simplify his table so that it was easier to construct the column graph. The simplified table (shown in table 1.5) and column graph (shown in figure 1.34) make it easier for others to read the results, and easier for Sean to see patterns and draw conclusions.

TABLE 1.5 Average heights of mud in water from three different areas

Water sample	Average height of mud (mm)			
	Day 1	Day 2	Day 3	Day 4
1. Home creek	4.2	4.8	4.3	4.5
2. School creek	2.2	2.7	2.3	2.2
3. Barnes River	0.5	1.5	0.7	0.5

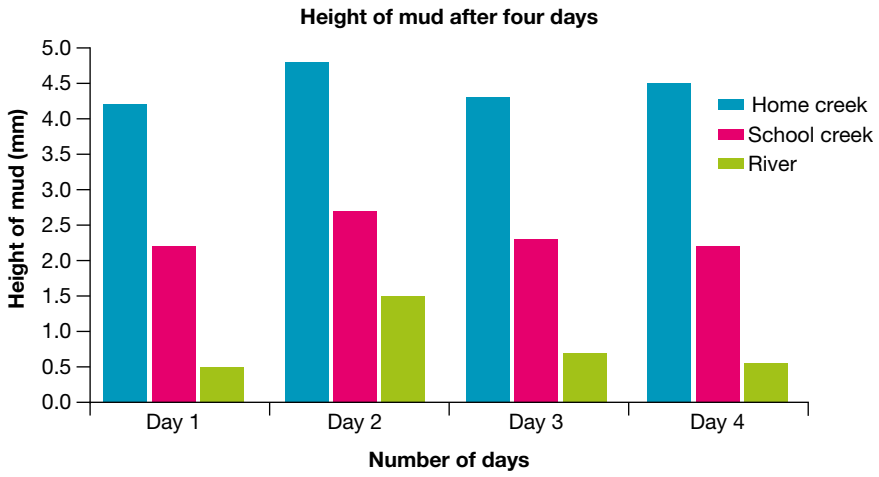

FIGURE 1.34 Sean's graph makes it easier to see patterns and draw conclusions.

1.10.3 Being critical

Sean was pleased with his results and was able to draw conclusions. In the discussion section of his report, he suggested that further studies be done. The turbidity was affected by weather conditions and the sampling needed to be done over a longer period, and in different weather conditions. Sean had recorded weather details on each day that he sampled water and was able to explain the very high mud level in the river on day 2. It is almost always possible to suggest improvements to your experiments.

1.10.4 Drawing conclusions

Sean's hypothesis, that the clearest water would be in the river, was supported. The conclusions he drew were as follows:

1. The home creek has the muddiest water, with sample values ranging from heights of 4.2 to 4.8 mm of mud per 200 mL of water. The school creek has moderate amounts of mud compared to the other two samples. Sample values ranged from 2.2 to 2.7 mm of mud per 200 mL of water. The river water is the clearest, with sample values of 0.5 to 1.5 mm of mud per 200 mL of water.
2. Weather conditions can alter the amount of mud in water bodies by either adding run-off from drains or stirring up the water. This was particularly noticeable in the samples taken from the river site on day 2, which followed a period of rain.

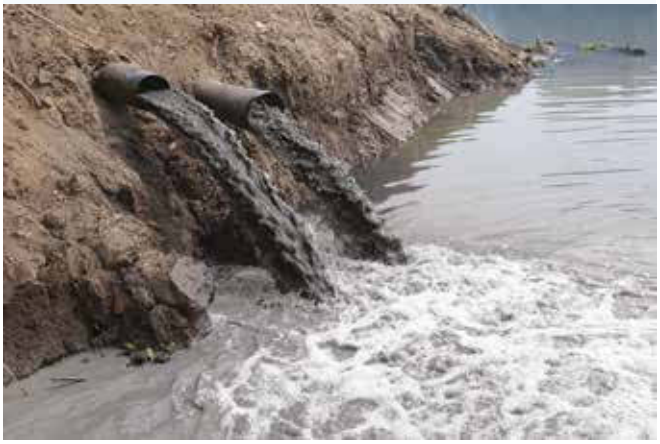

FIGURE 1.35 Chemical waste running into a river. How might you test for such materials in a water sample from this site?

on Resources

eWorkbooks Scientific investigation examples (ewbk-6561)
Drawing conclusions (ewbk-6563)

assesson Additional automatically marked question sets

1.10 Exercise

learnON

To answer questions online and to receive **immediate feedback** and **sample responses** for every question, go to your learnON title at www.jacplus.com.au.

Select your pathway

LEVEL 1	LEVEL 2	LEVEL 3
Questions	Questions	Questions
1, 3	2, 5	4, 6

Remember and understand

1. For Sean's experiment, identify the following.
   a. The independent variable
   b. The dependent variable
   c. The variables he controlled

Apply and analyse

2. Explain why a sample of distilled water was included in Sean's experiment.
3. Explain why Sean repeated the experiment three times on four separate days.
4. Explain why Sean used a column graph rather than another type of graph to present his results.

Evaluate and create

5. Suggest how Sean could improve the reliability and accuracy of his experiment.
6. In your opinion, is Sean's conclusion valid? Justify your answer.

Fully worked solutions and sample responses are available on your digital formats.

1.11 Using secondary sources to draw conclusions

LEARNING INTENTION

At the end of this subtopic you will be able to explain the importance of secondary evidence and use evidence that is valid and assists in drawing conclusions.

1.11.1 Ensuring validity in secondary sources

Part of science is being able investigate not just primary sources that you obtain in direct observation, but also secondary sources. It is important that any secondary evidence you use is valid and provides appropriate evidence to assist in drawing conclusions.

Secondary evidence that can assist you should have:

- a basis in facts derived from studies with high validity and minimal bias
- statistical evidence to support conclusions
- a clear distinction between correlation and causation — two variables may often have some correlation (they both increase, for example), but have no causation (one variable does not cause the change in value in the other)
- data from investigations that have a reproducible and reliable method (for example, using a large sample size and various control groups)
- peer-reviewed research formed from scientific ideas.

Using valid secondary evidence allows for the development of evidence-based arguments and for better conclusions to be drawn.

1.11.2 Is the evidence reliable?

When exploring secondary evidence, it is important to ensure that it is reliable.

Much of the information available to the public often lacks reliability and can confuse individuals about the key scientific ideas.

Many argue that we are currently in an age of information overload. We are constantly being bombarded with information from a variety of sources, many of these associated with the media. Some of the information that you are exposed to may not be accurate or the whole story. The information may be **biased** in the selection, emphasis, word choice and context used. It is important that when interpreting information, you are aware of these possible biases. You also need to be aware of your own biases!

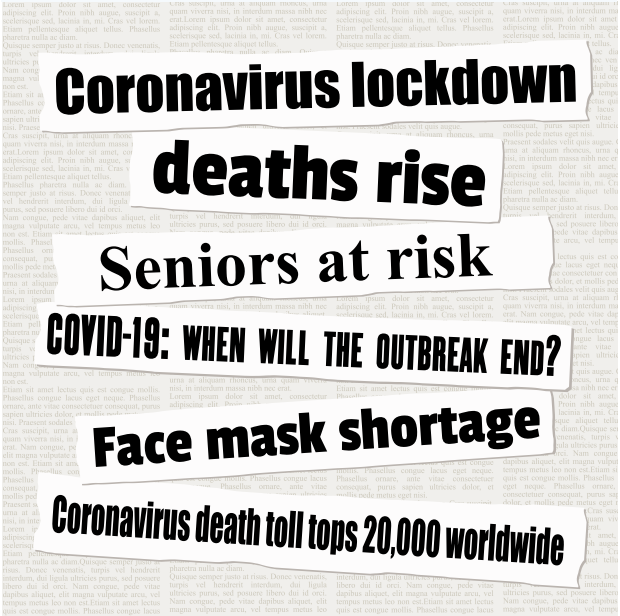

FIGURE 1.36 Do you know the full story looking at a headline?

In making sense of this new information, you need to focus on the ways in which you build your knowledge. How you — as a 'learner' at the centre of your learning — use your senses (for example, sight, hearing, smell, touch and taste) to *perceive* your world, and emotion, reason and language to *interpret* what you sense.

Considering all types of science-related media is important, to help critically analyse the validity of information and to evaluate conclusions.

Where can we get reliable information?

Government websites and those from educational institutions and established organisations are usually reliable. When using other websites, it is a good idea to look for dates and research the authors to see if the information is verifiable and current. You should try to use multiple sites to verify the data, and be cautious of sites that can be altered by the public (such as Wikipedia or social media). Google Scholar can be a good starting point to help find reliable sources of information.

DISCUSSION

Are websites that can be edited by the general public always unreliable? Discuss this and present your ideas to the class.

It can be helpful to look at the domain name of a website (the letters towards the end of the URL). Remember that a website address ending in '.au' means that it is registered in Australia, but some non-governmental Australian websites are registered in the United States and will not include the '.au'.

Peer-reviewed journals in science are also reliable sources of evidence, as the articles have been reviewed for quality of research, experimental reproducibility, accuracy and validity, and adhere to the required standards of a journal, ensuring articles are not biased.

It is also important to ensure that sites or authors of content being researched do not have any conflict of interest. For example, if an article is talking about an incredible new medication and data on this, but the author or organisation are funded by the drug manufacturer, a potential conflict of interest exists.

biased inclined towards a preference or prejudice

peer-reviewed evaluated scientifically, academically, or professionally worked by others working in the same field

TABLE 1.6 Examples of generic top-level domain names

Domain name contains	Source
.gov.au	Australian federal, state, territory and local government entities; cannot be edited by the general public
.gov	United States government entities; cannot be edited by the general public
.edu.au	Limited to Australian educational institutions including schools and universities; cannot be edited by the general public
.edu	Largely limited to American higher educational institutions (universities and colleges; not schools); cannot be edited by the general public
.org	Intended for use by not-for-profit organisations; some web pages can be edited by the public (for example, Wikipedia.org)
.com.au	Intended for commercial use, but now used within Australia across a range of sectors including businesses, not-for-profits, schools, individual people
.com	Intended for commercial use, but now used within the United States across a range of sectors including businesses, not-for-profits, schools, individual people
.net	Intended for networking technology organisations such as internet service providers, but now used across a range of sectors including businesses, not-for-profits, schools, individual people

on Resources

eWorkbooks Evaluating media reports (ewbk-6565)
Summarising secondary sources (ewbk-6567)

assesson Additional automatically marked question sets

1.11 Exercise

learnon

To answer questions online and to receive **immediate feedback** and **sample responses** for every question, go to your learnON title at www.jacplus.com.au.

Select your pathway

LEVEL 1	LEVEL 2	LEVEL 3
Questions 1, 3	Questions 2, 4	Questions 5, 6

Remember and understand

1. Explain the difference between a secondary and a primary source.
2. Outline three factors that are seen in reliable sources of secondary evidence.

Apply and analyse

3. Describe how you may be able to use editable websites such as Wikipedia to find reliable sources of information.
4. Explain why you might also use secondary evidence in a scientific report if you have already gathered primary evidence.
5. Explain the link between bias and conflict of interest.

Evaluate and create

6. A student has used the following sources of information for their secondary evidence to support findings they made in an investigation:
   - three peer-reviewed journals
   - an article by the Department of Health on the Australian government website
   - a Twitter post by a well-known immunologist
   - two articles from the *Herald Sun* site (heraldsun.com.au) or similar.

   Evaluate each of the sources of secondary evidence, summarising assumptions that can be made about their reliability and validity.

Fully worked solutions and sample responses are available on your digital formats.

1.12 Using spreadsheets

LEARNING INTENTION

At the end of this subtopic you will be able to use a spreadsheet to record, graph and analyse data.

1.12.1 The advantages of spreadsheets

A spreadsheet is a computer program that can be used to organise data into columns and rows.

Once the data are entered, mathematical calculations, such as adding, multiplying and averaging, can be carried out easily using the spreadsheet functions.

Spreadsheets have many advantages over handwritten or word-processed results. For example, with spreadsheets you can:

- make calculations quickly and accurately
- change data or fix mistakes without redoing the whole spreadsheet
- use the spreadsheet's charting function to present your results in graphic form.

1.12.2 Elements of a spreadsheet

Although there are a number of spreadsheet programs available, they all have the same basic features and layout, as shown in example 1. The data shown are from a student research project about the different factors on the growth of bean plants.

1.12.3 Entering data into cells

You can enter different types of data into a cell:

- a number or value
- a label; that is, text (for titles and headings)
- a formula (an instruction to make a calculation).

Decide in which cell you want to insert the data (the active cell). Type the data in the cell and press 'Enter'. To edit or change the data, simply highlight the cell and type in the new data — it will replace the old data when you press 'Enter'.

ELEMENTS OF A SPREADSHEET: Example 1

- At the top of the spreadsheet are the toolbar and formula bar.
- A *row* is identified by a number; for example, 'row 1' or 'row 2'.
- A *column* is identified by a letter; for example, 'column A' or 'column B'.
- A *cell* is identified by its column and row address. For example, 'cell G3' refers to the cell formed by the intersection of column G with row 3. In this example, cell G3 is the active cell (shown by its heavy border). The active cell address and its contents (once data are entered) are shown to the left of the formula bar.
- A *range* is a block of cells. For example, 'range C3:F4' includes all the cells in columns C through to F and rows 3 through to 4.

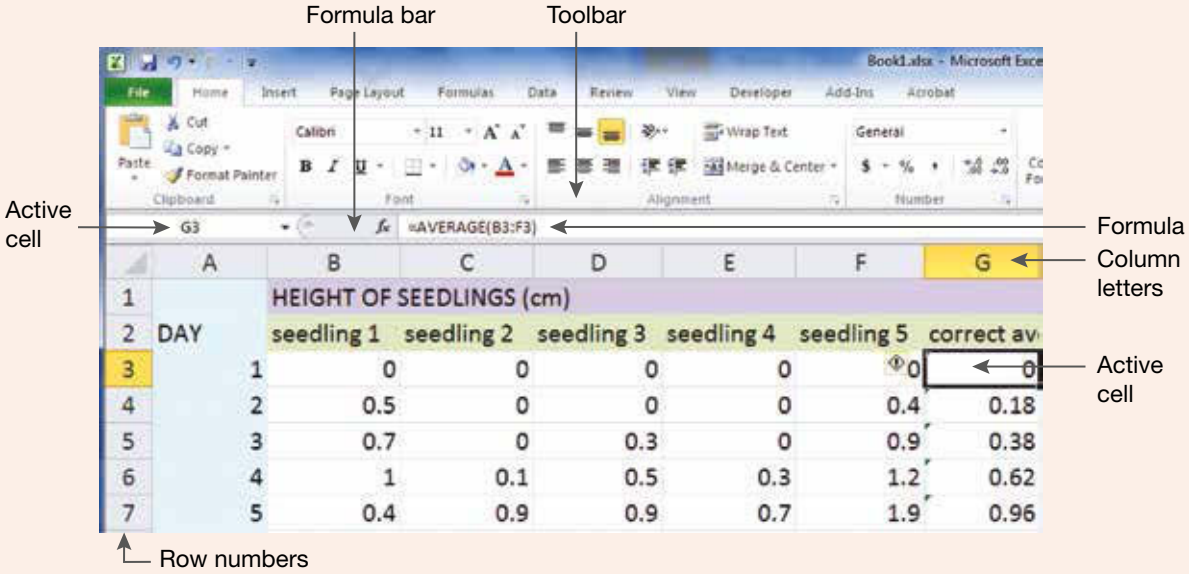

FIGURE 1.37 Key components in an Excel spreadsheet

1.12.4 Creating formulae

To create a formula, you need to start with a special character or symbol to indicate that you are keying in a formula rather than a label or value. This is usually one of the symbols =, @ or +, depending on the spreadsheet program. For example, a formula to add the contents of cell B1 to cell C1 would take one of the following forms: =B1+C1 or @B1+C1 or +B1+C1.

Once you have entered the formula in a cell, the result of the calculation, rather than the formula, will be shown. The formula can be seen in the status bar when the cell is active (see example 2). If you subsequently needed to change the values in B1 or C1, the spreadsheet will automatically use the formula to recalculate and show the new result.

The symbols used for mathematical operations in spreadsheets are:

+ for addition

– for subtraction

* for multiplication

/ for division.

CREATING FORMULAE: Example 2

The spreadsheet in example 1 has been further developed. Formulae have now been entered to average the heights of the seedlings.

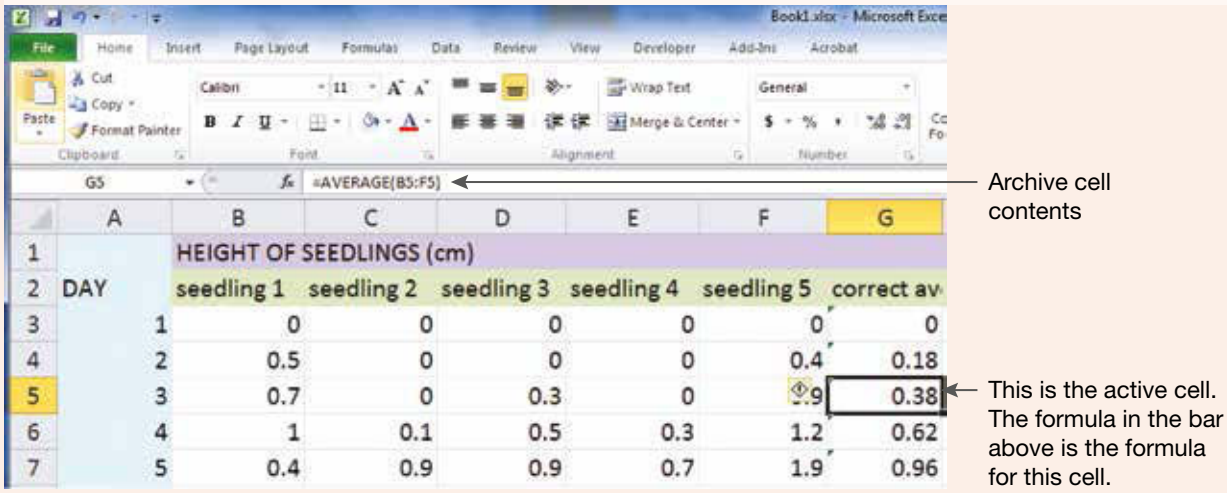

FIGURE 1.38 Using an Excel sheet to calculate averages

	A	B	C	D	E	F	G
1		HEIGHT OF SEEDLINGS (cm)					
2	DAY	seedling 1	seedling 2	seedling 3	seedling 4	seedling 5	correct av
3	1	0	0	0	0	0	0
4	2	0.5	0	0	0	0.4	0.18
5	3	0.7	0	0.3	0	0.9	0.38
6	4	1	0.1	0.5	0.3	1.2	0.62
7	5	0.4	0.9	0.9	0.7	1.9	0.96

1.12.5 Using functions

Some common types of calculations are built into the spreadsheet, so that you don't always need to type out the full formulae. These are called **functions**. All functions have two parts: the name and a value (called the **argument**) that the function will operate on. The value is normally placed in parentheses, (), and can be written as a set of numbers or as a range (a block of cells). For example, a function to calculate the average of the amounts entered in cells B1, B2, B3 and B4 would be written: =AVERAGE(B1:B4).

TABLE 1.7 Common spreadsheet functions

Name	Application	Example	Result
AVERAGE	calculates the average of the argument values	=AVERAGE(1,2,3,4)	2.5
COUNT	counts the number of values in the argument	=COUNT(A3:A6)	4
MAX	returns the largest value in the argument	=MAX(1,9,5)	9
MIN	returns the smallest value in the argument	=MIN(1,9,5)	1
MODE	returns the most common value in the argument	=MODE(1,1,5,5,1)	1
MEDIAN	returns the median value of the argument values	=MEDIAN(1, 2, 3, 5, 6)	3
ROUND	rounds the argument to the number of decimal places specified	=ROUND(12.25,1)	12.3
SUM	calculates the sum of the values in the argument	=SUM(1,9,5)	15
MEDIAN	returns the median (middle) value of the argument values	=MEDIAN(1,2,3,4,5)	3

1.12.6 Copying cells

Spreadsheets have a command that allows you to copy a formula or value from one cell to another cell (or into a range of cells). This is usually found in the *Edit* menu in the Home tab (*Fill Down* or *Fill Right*).

functions common type of calculation built into spreadsheets

argument value that a function in a spreadsheet will operate on

The way a formula is copied depends on whether the cell references use:

- **relative referencing**, which you use when you want the cell address in the formula to change according to the relative location of the cell that you have copied it to. Example 2 in section 1.12.4 uses relative referencing. The formula AVERAGE(B5:F5) in the active cell G5 was copied downwards, so that there was no need to type the formulae in the rest of the column. The formula in the next cell (G6) is therefore AVERAGE(B6:F6) and so on.
- **absolute referencing**, which you use when you want a cell address in the formula to be constant, no matter where it is copied to. Absolute referencing is denoted by the symbol $ placed in the cell address. For example, B3 (see example 3).

COPYING CELLS: Example 3

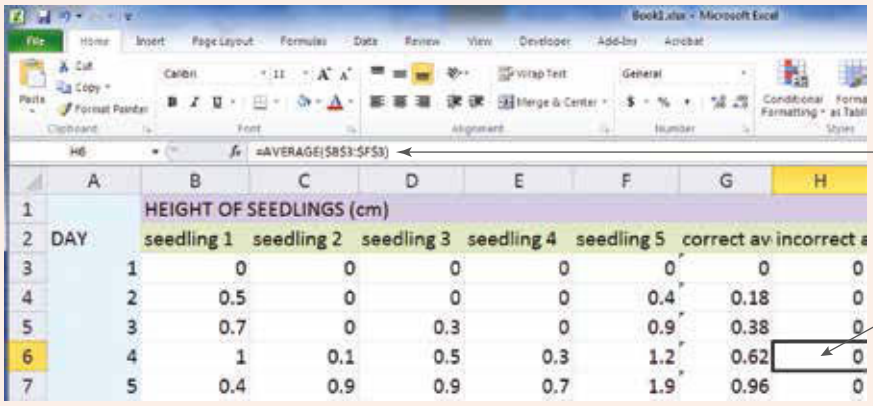

FIGURE 1.39 Using absolute referencing in a spreadsheet

The formula has a $ sign in front of the cell coordinates, so that the coordinates do not adjust automatically as the row number changes.

The formula above is the formula for this cell in row 5.

1.12.7 Formatting cells

Investigate your spreadsheet program (most come with a tutorial) to learn how to use other useful features such as:

- adding and deleting rows or columns (useful if you have forgotten to include some calculations in your planning or decide you don't need some items)
- changing column widths (to show the full cell contents when the data are longer than the default column width) and changing row heights so that you can use larger font sizes for titles and headings
- inserting horizontal or vertical lines to improve the presentation of your spreadsheet
- changing cell formats to control how the data are to be displayed, such as using different fonts and character styles (underlining, bold, italic).

You can also format numeric values in a variety of ways. For example, the *Fixed* or *Number* format will display values to the number of specified decimal places. The *Percent* format will display values as a percentage, to the number of specified decimal places.

Once you have keyed in your data and included any necessary calculations, print out your spreadsheet and save it to a disk so that you can store the document and use it later.

1.12.8 Spreadsheet graphics

The three main types of graphs — pie, bar and line graphs — can usually be produced by a spreadsheet. It means that you can easily display your results graphically, but you still need to decide which is the most appropriate type of graph for your data.

relative referencing used in a spreadsheet when the cell address in the formula is changed

absolute referencing used in a spreadsheet when a cell address in the formula remains constant, no matter where it is copied to

The first step in producing a spreadsheet graph is to select the block of the cells that contains the data to be graphed. Use the spreadsheet's charting function, which usually brings up a window where you can indicate the type of graph, and add title and label details. When you are satisfied with the result, you can display and print out your graph.

on Resources

eWorkbook Calculating using a spreadsheet (ewbk-6571)

assesson Additional automatically marked question sets

1.12 Exercise

learnon

To answer questions online and to receive **immediate feedback** and **sample responses** for every question, go to your learnON title at www.jacplus.com.au.

Select your pathway

LEVEL 1	LEVEL 2	LEVEL 3
Questions	Questions	Questions
1	2, 3	4

Remember and understand

1.

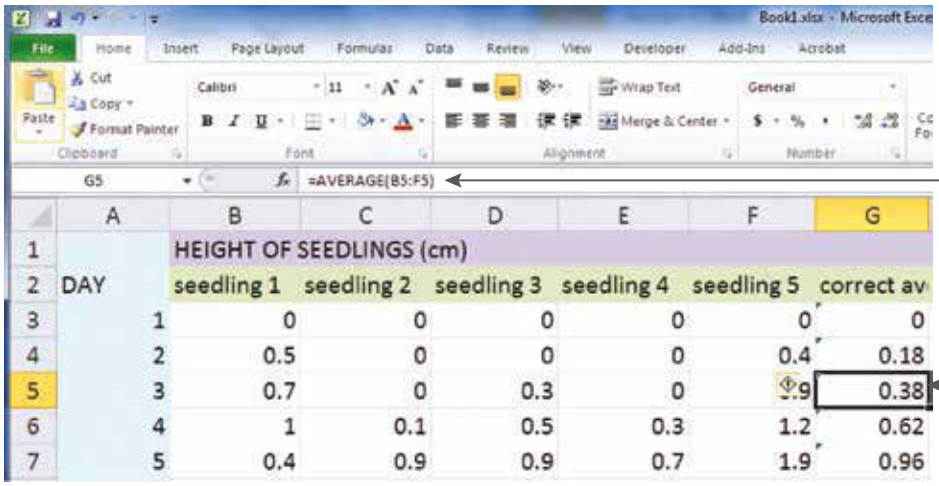

Look at the section of a spreadsheet provided and answer the following questions.

	A	B	C	D	E	F	G
1		HEIGHT OF SEEDLINGS (cm)					
2	DAY	seedling 1	seedling 2	seedling 3	seedling 4	seedling 5	correct av
3	1	0	0	0	0	0	0
4	2	0.5	0	0	0	0.4	0.18
5	3	0.7	0	0.3	0	0.9	0.38
6	4	1	0.1	0.5	0.3	1.2	0.62
7	5	0.4	0.9	0.9	0.7	1.9	0.96

   a. What does cell G3 contain?
   b. Does cell E2 contain a value or a label?
   c. If the formula in cell G4 is AVERAGE(B4:F4), what would the formula be in cells G5 and G6?
2. The following table 'Time taken to evaporate different substances' shows the results of an experiment that tested the amount of time taken for eucalyptus oils and other substances (0.1 mL of each) to evaporate at a constant temperature. The experiment was performed twice.
   a. Enter the data into a spreadsheet.
   b. Use the spreadsheet function to calculate the average time that each substance took to evaporate.

TABLE Time taken to evaporate different substances

Substance	Time (s)	
	Trial 1	Trial 2
Methylated spirits	4.17	1.85
Turpentine	63.48	43.02
Water	54.42	57.05
Oil from *E. rossi*	195.92	191.23
Oil from *E. nortonii*	103.99	105.39

Apply and analyse

3. The following table shows the distance travelled by Jesse at 3-second intervals during a 100-metre sprint. The data were recorded during the sprint by attaching a paper tape to Jesse's waist. As he ran, the tape was pulled through a timer that printed a dot every 3 seconds.

TABLE Distance and speed traveled in 3-second intervals

Time (s)	Distance travelled in time interval (m)	Average speed for time interval (m/s)
0	0	
3	35	
6	25	
9	15	
12	15	
15	10	

a. Enter the data into a spreadsheet. Calculate the average speed travelled in each 3-second interval by applying a formula to the first cell in the column, and then copying it down. Remember that average speed can be calculated by dividing the distance travelled by the time taken:

$$\text{Speed} = \frac{\text{distance}}{\text{time}}$$

b. Calculate Jesse's average speed over the total time.

Evaluate and create

4. The following data were collected by two car servicing centres in Canberra, at the request of a student. The table shows the level of carbon monoxide and carbon dioxide emissions (as a percentage of total emissions) from cars of various ages.

TABLE Carbon monoxide and carbon dioxide emissions of cars by year of manufacture

Year car manufactured	Carbon monoxide (%)	Carbon dioxide (%)
1977	3.17	11.8
1983	2.48	13.6
1985	3.70	11.4
1987	1.60	13.1
1989	1.08	10.2
1996	0.19	15.2

a. Enter the data into a spreadsheet and create a graph to display these results.

b. Create formulae to work out the average carbon monoxide and carbon dioxide emissions for:

- **i.** cars manufactured up to 1985
- **ii.** cars manufactured from 1987 onwards.

c. Car manufacturers were required to install catalytic converters in cars made after 1986. Catalytic converters cut down carbon monoxide emissions by converting some of the carbon monoxide to carbon dioxide. What can you conclude from these data about the success of catalytic converters?

Fully worked solutions and sample responses are available in your digital formats.

1.13 SkillBuilder — Using a spreadsheet

online only

How do you use a spreadsheet to record, analyse and graph your results?

Spreadsheets, through programs such as Excel, provide very powerful ways to identify trends and patterns in your data. They allow for data to be recorded in cells to format tables, and allow for the quick analysis of data and creation of different types of graphs.

Select your learnON format to access:

- an overview of the skill and its application in science (Tell me)
- a video and a step-by-step process to explain the skill (Show me)
- an activity and interactivity for you to practise the skill (Let me do it)
- questions to consolidate your understanding of the skill.

on Resources

Video eLesson	Using a spreadsheet (eles-4230)
Interactivity	Using a spreadsheet (int-8160)
eWorkbook	SkillBuilder — Using a spreadsheet (ewbk-6573)

1.14 Using data loggers and databases

LEARNING INTENTION

At the end of this subtopic you will be able to use a data logger and create a simple database.

1.14.1 The data logger

A data logger is a device that stores a large number of pieces of information (data) sent to it by sensors attached to it.

The data logger can transfer this data to another device, such as a graphing calculator or, more commonly, a computer, which can use data logger software or a spreadsheet program to manipulate the data (see subtopic 1.12). Usually the computer or calculator graphs the collected data, and we can use these graphs to see patterns and trends easily.

When can a data logger be used?

Data loggers are particularly useful whenever an experiment requires several successive measurements. Sometimes, these measurements will take place over several hours or days — such as when measuring the way air pressure varies with the weather. Sometimes, many measurements must be taken over a short time interval — such as when measuring changes in air pressure as sound waves pass by. Data loggers are very flexible and can help scientists gather and analyse data for these types of experiments, as well as many others.

CASE STUDY: Using data loggers in endothermic and exothermic reactions

In an experiment, we investigate temperature changes in chemical processes. In addition to the laboratory equipment required for this experiment, including safety glasses, we will need a data logger with a temperature sensor attached to it. The data logger will need to be attached to a computer on which the data logger software has been installed.

Citric acid and baking soda

For this part of the experiment, we will need baking soda, citric acid, a beaker, a foam cup, other necessary laboratory equipment such as safety glasses, as well as a data logger and temperature sensor. We will use 30 mL of citric acid and 10 g of baking soda. These items are shown in figure 1.40. We set the run time to 200 seconds and the data collection rate to once per second. We insert the temperature sensor into the acid, press a button on the data logger to start data collection and then add the baking soda to the acid. The data logger collects the data, which the computer software automatically graphs after completion, as shown in figure 1.41.

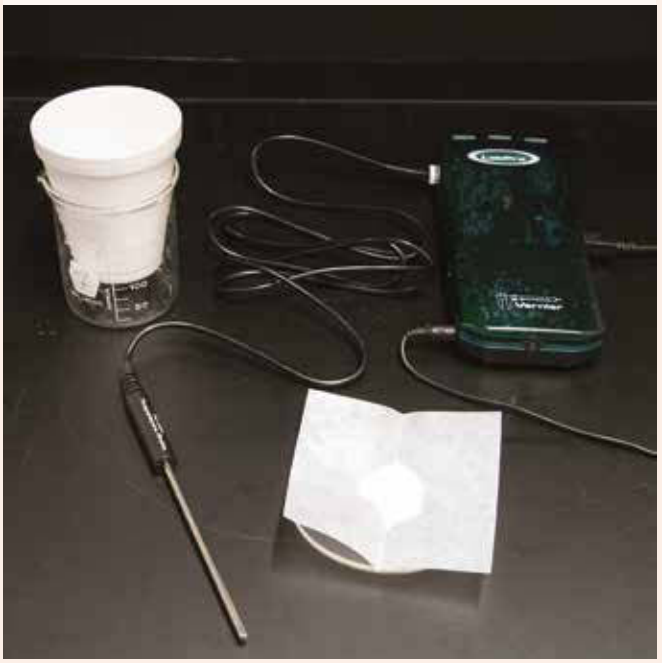

FIGURE 1.40 The equipment required for citric acid and baking soda

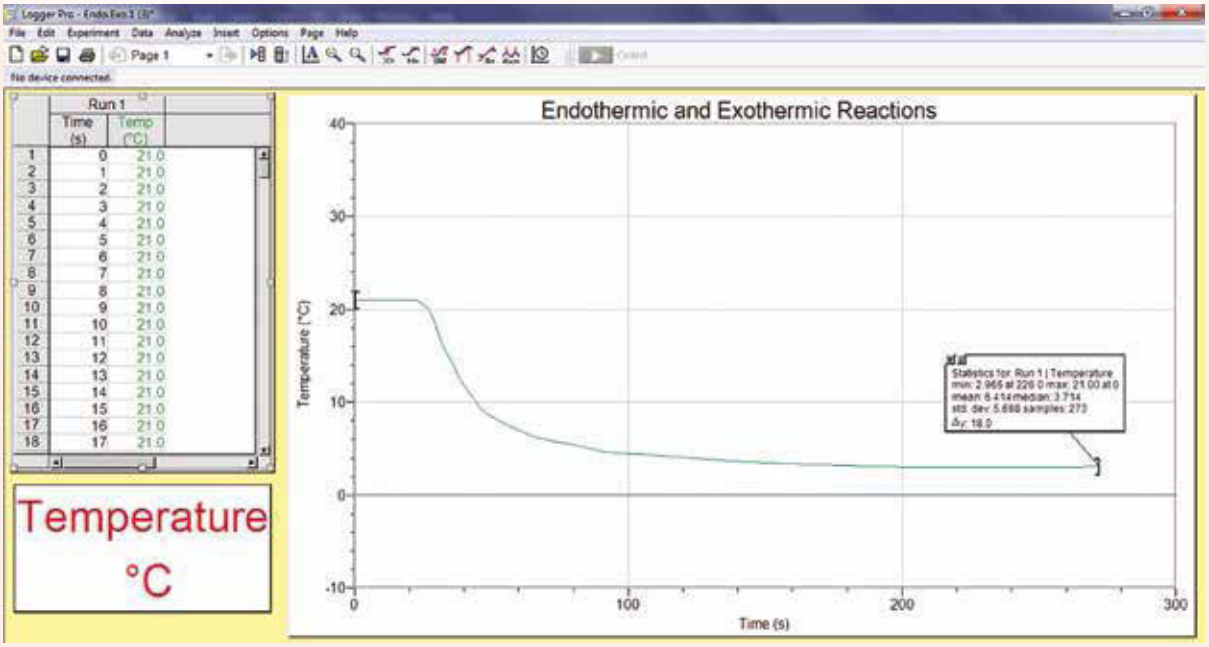

FIGURE 1.41 Graphed data from a data logger in the investigation

elog-0743

INVESTIGATION 1.3

Exothermic and endothermic processes

Aim

To use a data logger to measure change in temperature and compare this to using a thermometer

Materials

- safety glasses
- 20 g baking soda (dissolved in 100 mL water)
- 60 mL citric acid
- thermometer
- 1 test tube
- test tube rack
- balance
- stirring rod
- temperature probe
- data logger
- laptop

Method

1. Pour 10 mL of citric acid solution into a test tube in a test tube rack.
2. Place a thermometer in the water in the test tube and allow it to come to a constant temperature.
3. Record the temperature of the water.
4. Use a balance to weigh 3 g of baking soda; add it to the water in the test tube and stir gently.
5. Observe the temperature of the solution as the baking soda dissolves in the water. Record the final temperature of this solution.
6. Repeat the above process using a data logger and temperature probe instead of the thermometer.

Results

Record your results for both your investigation with the thermometer and with the data logger.

Discussion

1. How did the results from the thermometer and results for the data logger compare?
2. What variables did you need to keep constant?
3. Outline any errors that may have occurred in your investigation.
4. Describe three suggestions for improvement.
5. Which method was more accurate? How do you know?

Conclusion

Summarise your findings about using a data logger to measure change in temperature and compare this with a thermometer.

1.14.2 Using databases

Databases are simply information or data arranged in one or more tables. We use databases every day; for example, when we look up information in the index of a book.

An electronic database is a powerful computer application and is an important tool for a business, an organisation or a scientist. A database's design is crucial to its usefulness, so a database must be designed with ease of searching uppermost in mind. Many programs can be used to create electronic databases, including Microsoft Access.

on Resources

Weblink How to use Microsoft Access

assesson Additional automatically marked question sets

1.14 Exercise

learnON

To answer questions online and to receive **immediate feedback** and **sample responses** for every question, go to your learnON title at www.jacplus.com.au.

Select your pathway

LEVEL 1	LEVEL 2	LEVEL 3
Questions	Questions	Questions
1, 3	2, 5	4, 6

Remember and understand

1. Describe the purpose of a data logger.
2. List three examples where you could use a database in everyday life.
3. Outline two disadvantages of using a data logger.

Apply and analyse

4. Look at the graph shown in the figure 1.41 of the collected data produced by the computer for *citric acid and baking soda*.
   a. What was the temperature of the acid at the start of the experiment?
   b. What was the lowest temperature that the solution of acetic acid and baking soda reached? How long after first adding the baking soda did this occur?
   c. Is dissolving baking soda in citric acid an exothermic or endothermic process? How do you know?
5. Sensors are the devices that take the measurements that the data logger collects. Outline scientific investigations that could use data collected by sensors that measure:
   a. electric current
   b. acidity of solutions
   c. concentration of carbon dioxide in the air
   d. total dissolved solids (salt content)
   e. light intensity.

Evaluate and create

6. a. List the advantages of using a data logger over taking the measurements manually.
   b. Design an experiment in which using a data logger provides an advantage over manual data collection.

Fully worked solutions and sample responses are available in your digital formats.

1.15 Review

Access your topic review eWorkbooks

Topic review Level 1	Topic review Level 2	Topic review Level 3
ewbk-6575	ewbk-6577	ewbk-6579

on Resources

1.15.1 Summary

Thinking flexibly

- It is important to think both critically (use information to guide decision-making) and flexibly (consider different viewpoints) in science.
- Some ways to analyse science include: inductionism (proven knowledge through first-hand data), falsification (theories are educated guesses that cannot be proven beyond reasonable doubt) and through paradigms (ways of thinking).
- Both verbal and non-verbal parts of communication are important to convey meaning and attitudes.
- Paralanguage is used to describe non-verbal parts of communication. This communication is about the way something is said, including pitch, speed, inflections, facial expressions and gestures.
- A theory is a well-supported explanation of a phenomena, based on investigations, research and observations. In science, theories are often tested using the scientific method.

Science and ethics

- In science, ethical considerations need to be balanced with goals, rights, needs and duties.
- Ethics involve your moral values and interact with science in a variety of ways.
- There are five main principles of ethics: integrity, justice, beneficence, non-maleficence and respect/autonomy.

Designing and conducting your own investigation

- You should follow the scientific method when conducting an investigation.
- After you select a topic, you should turn this into a research question, which is specific and able to be investigated.
- Variables are factors that an investigator can control, change or measure.
- An independent variable is manipulated by the investigator.
- A dependent variable is measured by the investigator and is influenced by the independent variable.
- A controlled variable is one that is kept the same in an investigation across all trials — there are usually numerous controlled variables in an experiment.
- An aim is a one- to two-sentence outline of the purpose of the investigation, linking the dependent and independent variables.
- A hypothesis is a tentative, testable and falsifiable statement for an observed phenomenon and acts as a prediction for the investigation.
- Part of scientific method or process is designing an experiment, conducting the experiment and analysing the results.
- You should ensure that the data you collect is precise and accurate.
- Graphs and tables are very important and display your results to see trends and patterns.

Using secondary sources to draw conclusions

- It is vital to ensure that secondary data used is both reliable and valid.
- Secondary data can help support the findings made in investigations and the primary data obtained.
- When using secondary data, it should not be biased and should have no conflict of interest.

Using spreadsheets, data loggers and databases

- Spreadsheets and databases can help organise your information.
- Spreadsheets contain many functions that can be used to extract information from data or perform calculations automatically.
- Data loggers allow you to get more accurate information over time.
- Some data loggers are also able to plot the data they record to provide accurate graphs automatically.
- Databases are information or data arranged in one or more tables. Spreadsheets can be used to draw conclusions about the data in a database.

1.15.2 Key terms

absolute referencing used in a spreadsheet when a cell address in the formula remains constant, no matter where it is copied to
accurate an experimental measurement that is close to a known value
analyse examine methodically and in detail to answer a question or solve a problem
argument value that a function in a spreadsheet will operate on
beliefs feelings or mental acceptance that things are true or real
biased inclined towards a preference or prejudice
blog a personal website or web page where an individual can upload documents, diagrams, photos and short videos
calibration the process whereby a measuring instrument is restored to accuracy
control an experimental set-up in which the independent variable is not applied
controlled variables the conditions that must be kept the same throughout an experiment
dependent variable a variable that you measure that can be influenced by changes to the independent variable
duty moral obligation or responsibility
ethics the system of moral principles on the basis of which people, communities and nations make decisions about what is right or wrong
fair testing a method for determining an answer to a problem without favouring any particular outcome
falsification a credible hypothesis or theory should be able to be tested to be potentially disproved or contradicted by evidence
functions common type of calculation built into spreadsheets
genetic modification the technique of modifying the genome of an organism
goal something that you want to achieve
human error mistakes made by the person performing the investigation
independent variable a variable that is deliberately changed during an experiment
inductionism a theory stating that with enough evidence, scientific theories can become universal laws
judgements opinions formed after considering available information
logbook a complete record of an investigation from the time a search for a topic is started
meniscus the curve seen at the top of a liquid in response to its container
need something that you require
opinions personal views or judgements about something
paradigms generally accepted perspectives, ideas or theories at a particular time
paralanguage non-verbal parts of communication; for example, the *way* something is said, rather than the words that are used
parallax error the effect where the position or direction of an object appears to differ when viewed from a different position
peer-reviewed evaluated scientifically, academically, or professionally worked by others working in the same field
placebo a medicine or procedure that has no therapeutic effect, used as a control in testing new drugs
precise multiple measurements of the same investigation being close to each other
proximate rules rules that govern the physical distance that is comfortable between people
random error an error that affects the precision of results
reflectiveness being self-aware, open-minded and sometimes standing back and looking at the big picture
relative referencing used in a spreadsheet when the cell address in the formula is changed
reliable data consistent data that is achieved when an investigation is replicated
replication repeating of an experiment to make sure you have collected reliable data
resilience the ability to tolerate feeling a little uncomfortable sometimes
resourcefulness taking responsible risks and using a range of appropriate learning tools and strategies
responsibility being able to manage yourself and your learning

right something you feel that you are entitled to

risk assessment a procedure that identifies the potential hazards of an experiment and gives protective measures to minimise the risk

scientific method a systematic approach to planning, undertaking research, and analysing data and observations

systematic error an error (often due to equipment) that affects the accuracy of results

theory a well-supported explanation of a phenomenon based on facts that have been obtained through investigations, research and observations

valid sound or true experiment that can be supported by other scientific investigations

values a deep commitment to a particular issue and serve as standards for decision making

on Resources

Digital document	Key terms glossary (doc-35060)
eWorkbooks	Study checklist (ewbk-6581) Literacy builder (ewbk-6582) Crossword (ewbk-6584) Word search (ewbk-6586)
Practical investigation eLogbook	Topic 1 Practical investigation eLogbook (elog-0737)

1.15 Exercise

learnON

To answer questions online and to receive **immediate feedback** and **sample responses** for every question, go to your learnON title at www.jacplus.com.au.

Select your pathway

LEVEL 1	LEVEL 2	LEVEL 3
Questions 1, 2, 6, 13	Questions 3, 4, 8, 9, 14	Questions 5, 7, 10, 11, 12

Remember and understand

1. Match the words in the following list with their meanings.

Words	Meanings
a. Conclusion	**A.** Concerns that deal with what is morally right or wrong
b. Abstract	**B.** The variable that is deliberately changed in an experiment
c. Discussion	**C.** The part of a journal article where a brief overview of the article is given
d. Results	**D.** A list of steps to follow in an experiment
e. Hypothesis	**E.** The answer to the aim or the problem
f. Ethical considerations	**F.** A list of equipment needed for the experiment
g. Independent variable	**G.** The variable that is measured in an experiment
h. Dependent variable	**H.** States what was seen or measured during an experiment. May be presented in the form of a table or graph.
i. Method	**I.** A sensible guess to answer a problem
j. Apparatus	**J.** The part of a report where problems with the experiment and suggestions for improvements are discussed

2. Describe the difference between an aim and a hypothesis in an investigation.
3. Explain and provide five examples of paralanguage.
4. List some of the factors affecting the decision about whether money is spent on finding a cure for a particular disease.

Apply and analyse

5. Should farmers be allowed to plant the type of crop they believe produces the best yield, irrespective of whether others object to the manner in which the crop was bred? Justify your response.
6. Should the labelling of genetically modified foods be compulsory? Explain your response.
7.

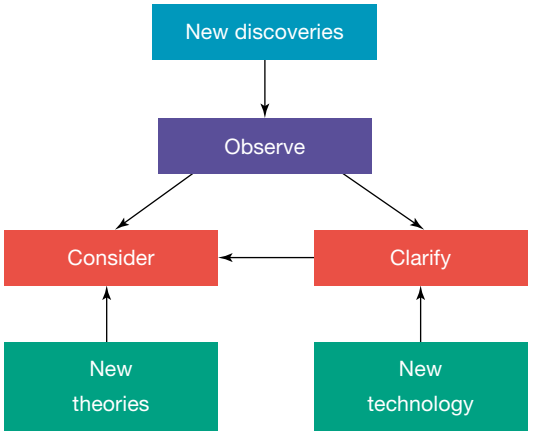

Carefully observe the flowchart provided.

   a. Do you think that this figure effectively summarises how we mix new information to rethink ideas and improve our scientific knowledge?
   b. Can you think of an example of how our scientific knowledge has developed in a way similar to that suggested by the model?
   c. Suggest how the model could be improved.
8. Research examples of drugs or tests that are known to encourage people to tell the truth.
   a. Find out how they work.
   b. Do you believe that you have the right not to be forced to tell the truth? Explain why.
   c. Do you think that lie detector tests and truth serums or treatments should be used to force people to tell the truth or test whether they are telling the truth? Justify your response.

Evaluate and create

9. Miranda wants to test the following hypothesis: Hot soapy water washes out tomato sauce stains better than cold soapy water.
   a. List the equipment she will need.
   b. Identify the independent and dependent variables in this investigation.
   c. List five variables that will need to be controlled.
   d. Outline a method that could be used to test the hypothesis.
   e. Miranda's results are shown in the table. Write a conclusion based on Miranda's results.

TABLE The effect of water temperature on stains during washing

Water temperature (°C)	Observations
20	Dark stain left after washing
40	Faint stain left after washing
60	No stain left after washing
80	No stain left after washing

10. Gemina and Habib want to investigate whether the type of surface affects how high a ball bounces. Habib thought the ball would probably bounce the highest off a concrete floor. They dropped tennis balls from different heights onto a concrete floor, a wooden floor and carpet. Their results are shown in the following table.

TABLE The average height of a ball bouncing on different surfaces at different distances

Distance ball dropped (cm)	Average height of bounce (cm)		
	Concrete	Wood	Carpet
25	22	14	8
50	46	34	18
75	70	50	26
100	94	66	34
125	X	85	Z
150	128	94	48
175	129	Y	50
200	130	100	51

a. Write a hypothesis for this experiment.
b. Construct a line graph of Gemina and Habib's results.
c. Use your graph to estimate the values X, Y and Z.
d. Identify two variables that had to be kept constant in this experiment.
e. Identify two trends in the results.
f. Do the results support the hypothesis you wrote?
g. Predict how high the tennis ball would bounce off each floor if it was dropped from a height of 225 cm.

11.

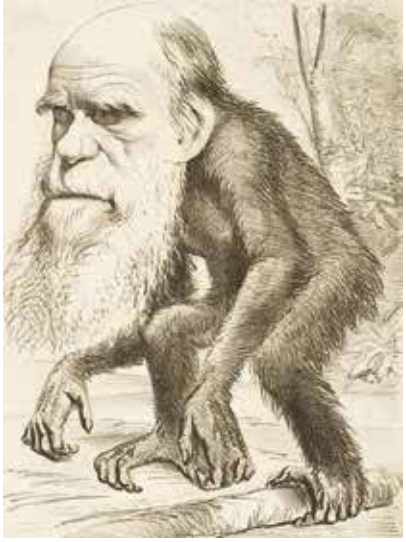

Charles Darwin's theory of evolution sat unpublished for over ten years before it was published as *On the Origin of Species*.

a. Research and outline why it took him such a long time to make his ideas public.
b. Many caricatures of Charles Darwin have appeared over the years. Suggest what the creator of the cartoon is suggesting. Do you consider this accurate in terms of Darwin's theory? Explain your answer.
c. Outline the key ways in which the theory of evolution differed from the accepted theological view of the time.
d. Identify the other scientist who is responsible for proposing the theory of evolution. Suggest why he is not as well known as Charles Darwin.
e. Identify at least five other people involved in the development and acceptance of the theory of evolution and state their key contribution.
f. If a scientist were to propose a new theory about creation that significantly differed from the currently accepted view, suggest how this might be received by the scientific community and the general public.
g. Suggest a possible alternative to the theory of evolution. Provide reasons to support your theory.

12.

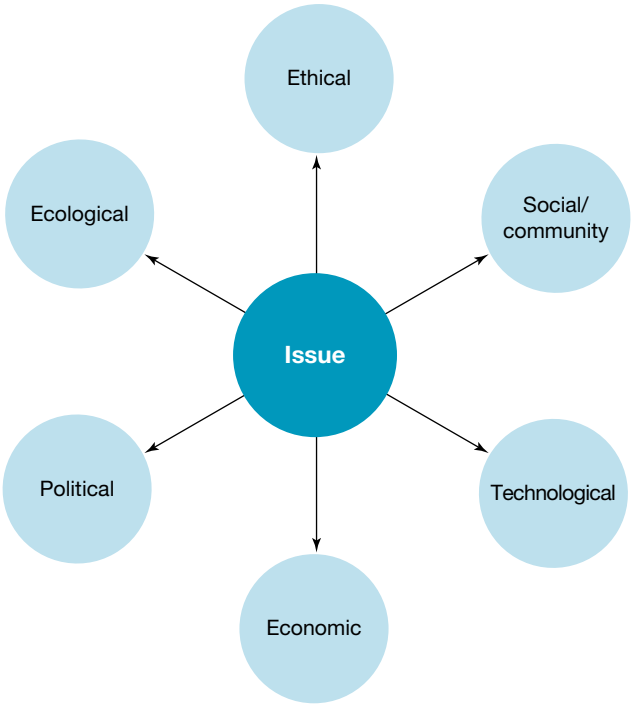

Use the issues mind map provided to help you identify various perspectives on one of the following issues.
    - Watering of gardens should be illegal.
    - Cars should be driven only when there are at least four occupants.
    - Scientists should be allowed to research whatever they want.
    - If a vaccine for the dangerous variant of H5N1 is synthesised, it should be given only to children under 10 years of age.

13. Scientific ideas and theories can change over time. Does this mean that those previously accepted were totally wrong? Discuss and justify your response.
14. Carefully read through each of the following statements. For each statement, decide whether you agree or disagree and then justify your response.
    - Scientific discoveries and understanding often rely on developments in technology and technological advances.
    - Financial backing from governments or commercial organisations determines the types of scientific research and development that are carried out.
    - Scientific understanding, models and theories are changed over time through a process of review by the scientific community.
    - The focus of scientific research can be influenced by the current values and needs of society.
    - Advances in science and technologies can have a significant effect on people's lives.
    - Scientific knowledge should be used to evaluate whether you should accept claims, explanations or predictions.

Fully worked solutions and sample responses are available in your digital formats.

on Resources

eWorkbook Reflection (ewbk-3038)

teachon

Test maker
Create customised assessments from our extensive range of questions, including teacher-quarantined questions.
Access the assignments section in learnON to begin creating and assigning assessments to students.

RESOURCE SUMMARY

on Resources

Below is a full list of **rich resources** available online for this topic. These resources are designed to bring ideas to life, to promote deep and lasting learning and to support the different learning needs of each individual.

1.1 Overview

eWorkbooks
- Topic 1 eWorkbook (ewbk-6530)
- Student learning matrix (ewbk-6534)
- Starter activity (ewbk-6532)

Video eLesson
- Meet Professor Veena Sahajwalla (eles-1071)

Practical investigation eLogbook
- Topic 1 Practical investigation eLogbook (elog-0737)

1.2 Thinking flexibly

eWorkbook
- Thinking tools and the language of learning (ewbk-6537)

Video eLessons
- Dark matter labs (eles-2688)
- Theoretical physicists of the twentieth century (eles-2687)
- Australia's top scientists (eles-1079)
- Hesperides science (eles-1078)

Practical investigation eLogbook
- Investigation 1.1: What are my beliefs and values? (elog-0739)

1.3 Science and ethics

eWorkbooks
- Science and ethics (ewbk-6539)
- Difficult decisions (ewbk-6541)

Video eLesson
- *Heliobacter pylori* bacteria (eles-2691)

Practical investigation eLogbook
- Investigation 1.2: Where do I stand on ethical issues in science? (elog-0741)

1.4 Designing and conducting your own investigation

eWorkbooks
- Setting up a logbook (ewbk-6543)
- Variables and controls (ewbk-6545)
- Organising and evaluating results (ewbk-6547)
- Components of a practical report (ewbk-6549)

Video eLesson
- A good experiment? (eles-2630)

Interactivity
- Pie graphs (int-4061)

1.5 SkillBuilder — Controlled, dependent and independent variables

eWorkbook
- SkillBuilder — Controlled, dependent and independent variables (ewbk-4630)

Video eLesson
- Controlled, dependent and independent variables (eles-4156)

Interactivity
- Controlled, dependent and independent variables (int-8090)

1.6 SkillBuilder — Writing an aim and forming a hypothesis

eWorkbook
- SkillBuilder — Writing an aim and forming a hypothesis (ewbk-4626)

Video eLesson
- Writing an aim and forming a hypothesis (eles-4155)

Interactivity
- Writing an aim and forming a hypothesis (int-8089)

1.7 SkillBuilder — Measuring and reading scales

eWorkbook
- SkillBuilder — Measuring and reading scales (ewbk-4620)

Video eLesson
- Measuring and reading scales (eles-4153)

Interactivity
- SkillBuilder — Measuring and reading scales (int-0201)

1.8 SkillBuilder — Creating a simple column or bar graph

eWorkbook
- SkillBuilder — Creating a simple column or bar graph (ewbk-4636)

Video eLesson
- Creating a simple column or bar graph (eles-1639)

Interactivity
- Skillbuilder — Creating a simple column graph (int-3135)

1.9 SkillBuilder — Drawing a line graph

eWorkbook
- SkillBuilder — Drawing a line graph (ewbk-4638)

Video eLesson
- Drawing a line graph (eles-1635)

Interactivity
- Skillbuilder — Drawing a line graph (int-3131)

1.10 Sample scientific investigation

eWorkbooks
- Scientific investigation examples (ewbk-6561)
- Drawing conclusions (ewbk-6563)

1.11 Using secondary sources to draw conclusions

eWorkbooks
- Evaluating media reports (ewbk-6565)
- Summarising secondary sources (ewbk-6567)

1.12 Using spreadsheets

eWorkbook
- Calculating using a spreadsheet (ewbk-6571)

1.13 SkillBuilder — Using a spreadsheet

eWorkbook
- SkillBuilder — Using a spreadsheet (ewbk-6573)

Video eLesson
- Using a spreadsheet (eles-4230)

Interactivity
- Using a spreadsheet (int-8160)

1.14 Using data loggers and databases

Practical investigation eLogbook
- Investigation 1.3: Exothermic and endothermic processes (elog-0743)

Weblink
- How to use Microsoft Access

1.15 Review

Digital document
- Key terms glossary (doc-35060)

eWorkbooks
- Topic review Level 1 (ewbk-6575)
- Topic review Level 2 (ewbk-6577)
- Topic review Level 3 (ewbk-6579)
- Study checklist (ewbk-6581)
- Literacy builder (ewbk-6582)
- Crossword (ewbk-6584)
- Word search (ewbk-6586)
- Reflection (ewbk-3038)

Practical investigation eLogbook
- Topic 1 Practical investigation eLogbook (elog-0737)

To access these online resources, log on to **www.jacplus.com.au**.

SkillBuilder — Controlled, dependent and independent variables

1.5.1 Tell me

What is the difference between controlled, dependent and independent variables?

In order to answer a question scientifically, a controlled investigation needs to be performed. In a controlled investigation every variable except the one being tested is held constant, which stops the results being affected by an uncontrolled factor. The variable that you are investigating is called the independent variable. The variable that you are measuring is called the dependent variable.

What is the application of variables in science?

In many branches of science research, questions are being asked such as what is the best way of doing this, how can this be done faster or more efficiently, how can we cure this disease? In order to answer complicated questions, investigations must be carried out that are well thought out and planned so that the results can be trusted and repeated.

When creating scientific questions, developing aims and formulating hypotheses, it is vital to know which variables are which. Understanding variables ensures that a fair test is created and your questions, aims and hypotheses are specific and targeted.

1.5.2 Show me

How do you identify and use controlled, dependent and independent variables?

Materials

- 2 thermometers or temperature probes
- 2 identical glasses or beakers
- ice-cube trays that make cube-shaped iceblocks
- ice-cube trays that make spherical-shaped iceblocks
- 1 L of water
- measuring cylinder

Method

Step 1

Determine which variable you are changing and testing in your investigation; this is the independent variable. In this investigation, the aim is to investigate which iceblock's shape is most successful at reducing the temperature of the water.

Therefore, the independent variable is the shape of the iceblocks.

Step 2

Determine which variable you are measuring in your investigation. In this case it is the temperature of the water.

Step 3

Ensure a fair test is created by making sure all other variables are controlled. Consider all the factors that need to be controlled: the amount of water, the volume of the iceblock, the initial temperature of the water, the number of iceblocks and the time.

Step 4

Conduct the investigation.

Determine the volume of water needed to fill the spherical ice-cube tray by filling it using the measuring cylinder and recording the volume.

Using the measuring cylinder, fill the cube-shaped ice-cube tray with the same volume of water as used to fill the spherical ice-cube tray. Freeze both trays overnight for the same amount of time.

Step 5

Fill each glass to half its volume with water using the measuring cylinder to ensure each glass has the same volume in it. Add the thermometer or temperature probe to each glass. At the same time, add two spherical iceblocks to one glass but ensure it does not overflow and add the same number of cube iceblocks to the other glass ensuring that the water does not overflow.

Step 6

Measure and record the temperature in each glass until it stops falling and starts to rise. Repeat the experiment using the remaining iceblocks.

on Resources

eWorkbook SkillBuilder — Controlled, dependent and independent variables (ewbk-4630)

Interactivity Controlled, dependent and independent variables (int-8090)

1.5.3 Let me do it

Complete the following activities to practise this skill.

1.5 ACTIVITIES

1. For the previous investigation:
   a. identify the independent variable
   b. identify the dependent variable
   c. identify three controlled variables.
2. The investigation can be used to determine which iceblock cools a drink to the lowest temperature.
   a. Describe how this could be done.
   b. What is the dependent variable in this case?
3. To investigate various ways of keeping cut flowers alive, several different substances were added to the water in three identical vases. The substances were 5 g of sugar, 5 g of salt and 5 g of vinegar. A fourth vase was set up using only water with nothing added. A bunch of flowers was divided up so that there were the same number of individual flowers in each of the four vases.
   a. Identify the independent variable.
   b. Identify the dependent variable.
   c. Which two variables are controlled?
   d. Why was one vase set up with only water in it?

Checklist

I have:

- identified the dependant variable
- identified the independent variable
- identified the controlled variables.

SkillBuilder — Writing an aim and forming a hypothesis

1.6.1 Tell me

Why do we need to write aims and form hypotheses?

In science, we conduct investigations to gather data and results and draw conclusions. Every investigation requires an aim — a short statement of what we are trying to achieve. Alongside an aim, the ability to formulate predictions is important in science. This is done through the use of a hypothesis. Being able to write aims and hypotheses are vital skills for any scientist.

What is the application of aims and hypotheses in science?

A hypothesis is an idea that is based on observation, which can be tested in an investigation by experiment or data. Investigations can involve testing, field work, using models or simulations, finding and using information for various sources and conducting surveys.

The aim is a question or a statement about the direction of the scientific investigation. It provides a purpose of the investigation.

A hypothesis is an educated prediction of the outcome of an investigation, which can be supported or unsupported through the results of an investigation.

1.6.2 Show me

How do we write aims and form hypotheses?

Materials

- an idea for an investigation that interests you such as finding out if the bushfood, warrigal greens (scientific name: *Tetragonia tetragonioides*) grows best from seeds or from cuttings. Warrigal greens are an indigenous crop to Australia and New Zealand; the leaves are a tasty alternative to spinach.

Method

Step 1

To write an aim, you need to first identify your independent and dependent variables. The independent variable is what you are changing: Using seeds or cuttings from warrigal greens.

The dependent variable is what you are examining: The growth of warrigal greens.

Step 2

It often helps to write your idea as a scientific question; for example, how are warrigal greens best grown?

Step 3

Use this to develop your aim. An aim usually is in one of two formats:

a. to _____ **the independent variable** on **the dependent variable**
b. to _____ if **the dependent variable** is affected by the **independent variable**.

For this investigation, some example aims may be:

- to compare the difference between the use of seeds and cuttings on the growth of warrigal greens
- to observe if the growth of warrigal greens is affected by the use of seeds or cuttings during planting
- to determine whether warrigal green seeds or warrigal green cuttings result in the greatest amount of plant growth.

Step 4

Refine your aim into a hypothesis, in this case written as an íf' and ' then' statement. This should again link your variables. For example, if the same number of warrigal seeds and cuttings are planted and the two crops compared after one month, then the cuttings will produce a greater weight of picked leaves.

Step 5

Check that your hypothesis is able to be tested or backed up by data. In this case the two crops of leaves can be weighed and compared.

on Resources

eWorkbook SkillBuilder — Writing an aim and forming a hypothesis (ewbk-4626)

Interactivity Writing an aim and forming a hypothesis (int-8089)

1.6.3 Let me do it

Complete the following activities to practise this skill.

1.6 ACTIVITIES

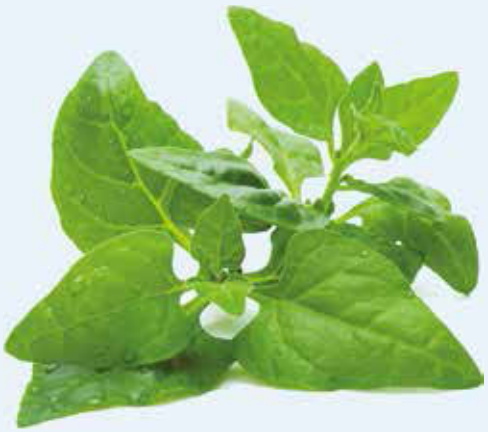

1. Decide if the statements below are true or false.
   a. The aim of an investigation starts with an idea or problem.
   b. The aim is written as an if– then statement.
   c. The hypothesis is written as a question.
   d. The hypothesis must be able to be tested by experiment results or data.
2. A student was interested in investigating how to grow the bushfood warrigal greens, using seeds, to produce a plentiful crop in the shortest amount of time. The student observed that some plant seeds germinate only when soaked in water or exposed to smoke.
   a. Write an aim for the student's investigation.
   b. From your aim, write a hypothesis for an investigation.
   c. Describe how your hypothesis could be tested.
3. a. Decide if each of the options below is written as an aim, a hypothesis or neither and then circle your choice.
      i. To determine how much rubbish is collected from my school in one day.
      ii. If the different colours of new cars purchased this year were calculated, then the most popular colour would be black.
      iii. Chocolate is the most popular snack food at my school.
      iv. If the temperature drops below five degrees Celsius for three days in a row then it will rain on the fourth day.
      v. To investigate how tall a wall mirror should be in order for me to see my full height (185 cm) from one metre away.
   b. For any of the options in part a, that is neither an aim nor a hypothesis, rewrite it as a possible hypothesis.

Checklist

I have:

- chosen an idea or problem that is not too general
- rewritten the idea as a question to form the aim
- developed my aim into a hypothesis in the form of an if– then statement
- checked to see if my hypothesis is able to be tested or backed up by data.

SkillBuilder — Measuring and reading scales

1.7.1 Tell me

Why do we need to measure and read scales?

When conducting experiments, it is critical that measurements and data are recorded accurately. Whether measuring volume or temperature, or interpreting alternate scales, it is important that they are recorded accurately.

What is the application of measuring and reading scales in science?

In science applications, measuring and reading scales are used to observe and record many variables including volumes of liquids or gas, mass, length and temperature. It is important that scales are used correctly to reduce random errors and ensure that the data obtained is accurate, in order to obtain valid conclusions.

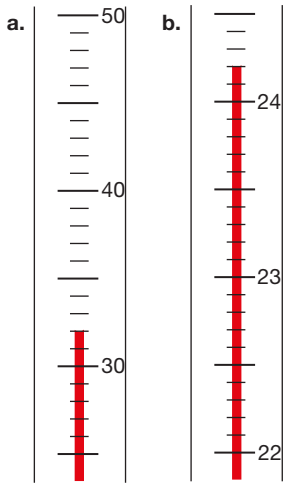

FIGURE 1 The temperatures measured by thermometers A and B are 32 °C and 24.2 °C, respectively.

1.7.2 Show me

How do we measure and read scales?

Materials

- thermometer with a liquid column (alcohol or mercury)
- 250 mL measuring cylinder or burette

Method

Step 1

A thermometer with a liquid column should have markings on its scale. Find the top of the measuring column and position your eye so that it is level with the top of the column. This will avoid any parallax errors in reading the temperature. Read the number on the largest scale division below the top of the column.

Step 2

Read the number on the largest scale division above the top of the column and count how many scale divisions there are between the lower and higher scale divisions. Divide the number of divisions into the temperature difference between the upper and lower scale divisions. This will give you the amount each scale division is worth. Count up from the lower scale division and read the correct temperature. If the column is in the middle of two divisions, the reading will be half a scale division above the lower reading.

Step 3

Liquids in containers such as measuring cylinders often have a curved surface at the top edge. The curve is called a meniscus. The edges of the meniscus may curve up or down. Locate the middle flat section of the meniscus and position your eye so it is level with it.

Step 4

Using the procedure in Step 2, read the volume of the middle flat section of the meniscus.

on Resources

- **eWorkbook** SkillBuilder — Measuring and reading scales (ewbk-4620)
- **Interactivity** SkillBuilder — Measuring and reading scales (int-0201)

1.7.3 Let me do it

Complete the following activities to practise this skill.

1.7 ACTIVITIES

1.

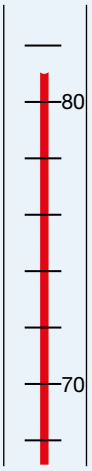

The diagram shows a portion of a thermometer measuring a temperature in degrees Celsius. Answer the questions that follow.

   a. i. Write the value of the lower scale marker.
      ii. Write the value of the higher scale marker.
      iii. Calculate the value of each scale division.
      iv. What is the reading of the red column of the thermometer?

2.

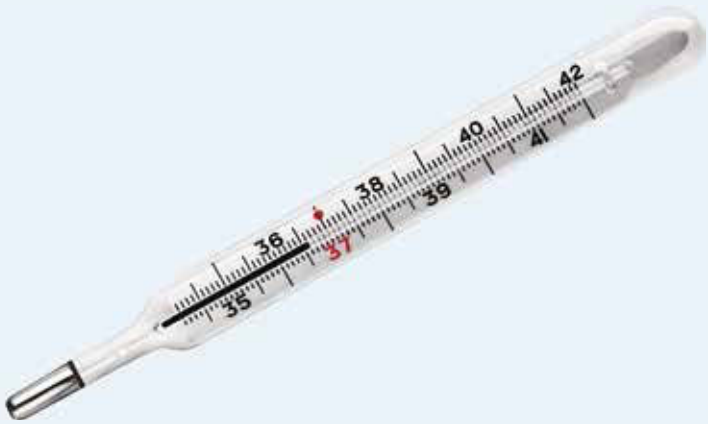

Human body temperature is normally 37 ˚C. If a person is said to be running a temperature, they may be suffering an illness. The thermometer below shows the temperature of a patient. Write the temperature that is shown.

3.

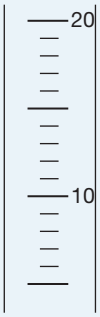

The diagram that follows represents a section of an alcohol thermometer. Colour in the centre strip to show a temperature of 14 °C.

4. a.

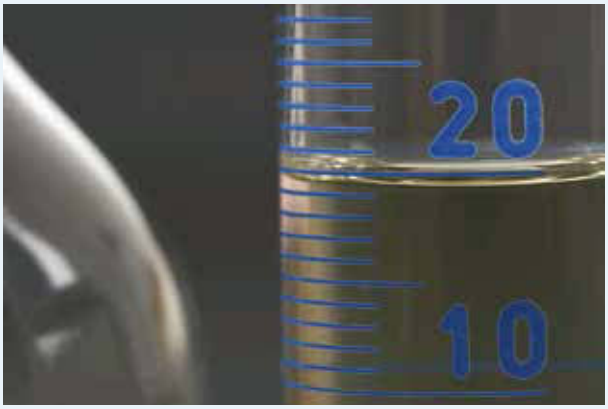

MC The photo below shows a measuring cylinder containing some water. Read the scale to determine the volume of water in the measuring cylinder. Select which of the available options is the correct reading.

A. 19.5 mL **B.** 20.5 mL **C.** 21.0 mL **D.** 22.0 mL

b. Give an explanation of how you reached your answer.

Checklist

I have:

- positioned my eye parallel with the top of the column or the meniscus of the liquid that is to be measured
- noted the lower scale reading below the column or meniscus
- noted the upper scale reading above the column or meniscus
- calculated the scale divisions between the upper and lower scale divisions and used this to count up from the lower division to take the column reading.

SkillBuilder — Creating a simple column or bar graph

1.8.1 Tell me

What are column or bar graphs?

Column graphs show information or data in columns. In a bar graph the bars are drawn horizontally and in column graphs they are drawn vertically. They can be hand drawn or constructed using computer spreadsheets.

How are column graphs useful?

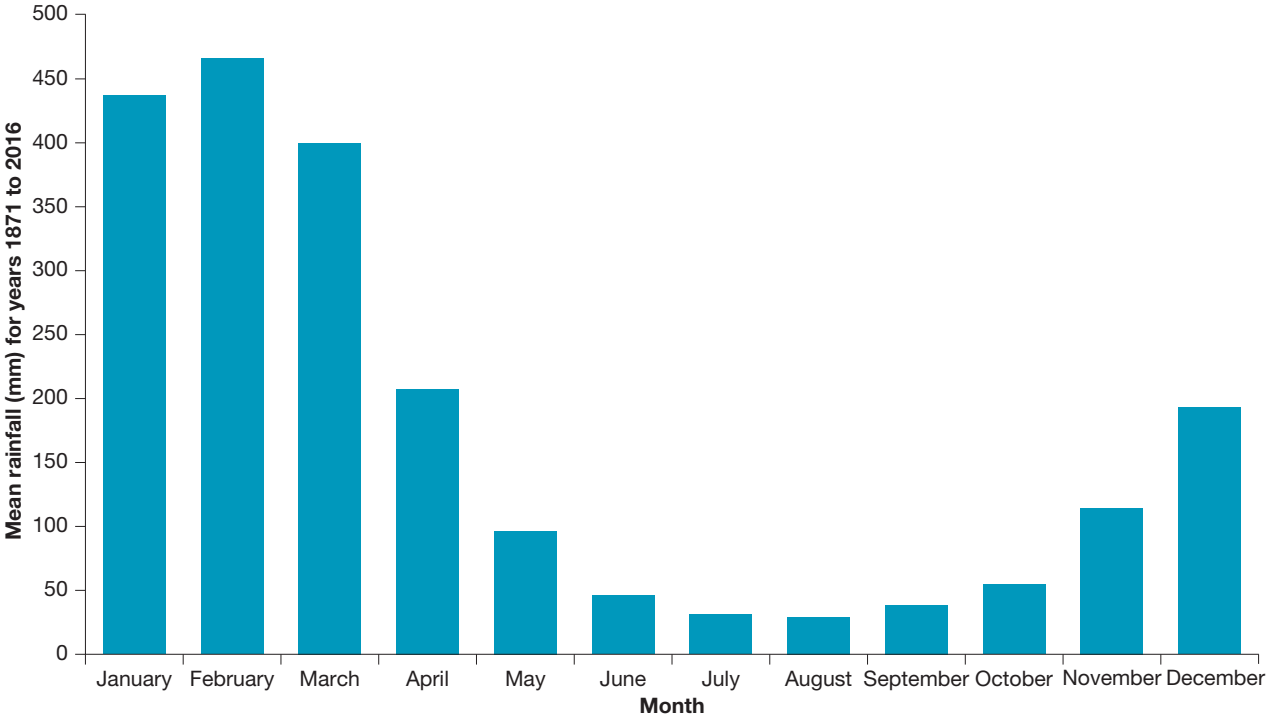

FIGURE 1 Rainfall at Darwin Airport

Source: © Bureau of Meteorology

Column graphs are useful for comparing quantities. They can help us understand and visualise data, see patterns and gain information. For example, we can use them to help understand rainfall patterns in different months (see figure 1).

A good column graph has:

- ruled axes
- labelled axes
- a space between each column
- a title
- the source of information.

What is the application of column or bar graphs in science?

Column or bar graphs are useful to compare or investigate one or more numerical variables across different categories. There are different types of column or bar graphs including individual, clustered and stacked.

1.8.2 Show me

How to complete a column graph

Materials

- a table of data (table 1)
- graph paper
- a pencil
- a ruler.

Model

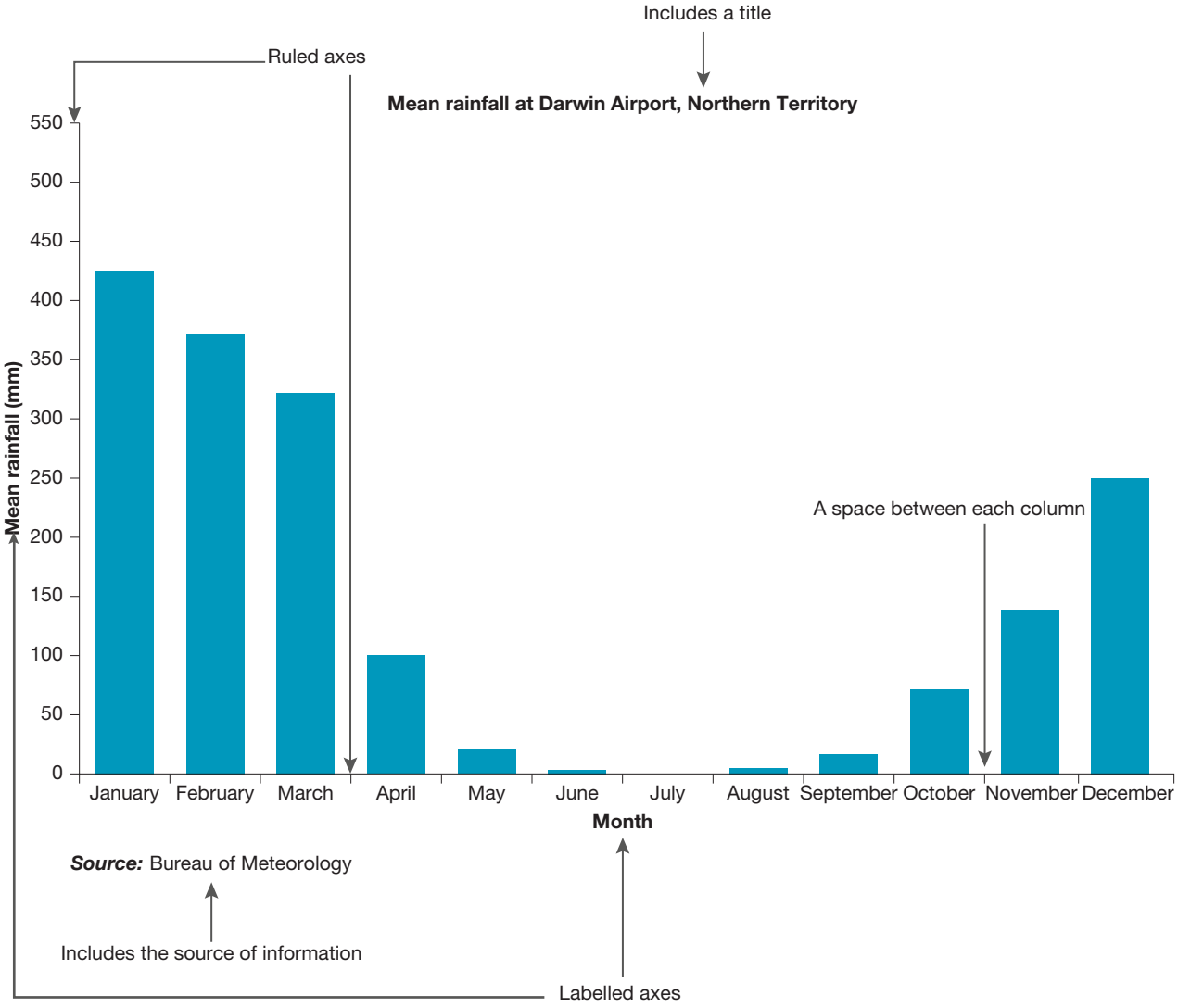

FIGURE 2 A labelled column graph

Method

Step 1

Examine the data. Decide on the scale to use for your vertical axis. For this example the vertical axis should start at zero and increase at intervals to suit the data. As the highest rainfall for any month for Cardwell is 465.9 mm, intervals of 50 would be suitable. For this exercise you could use 1 cm to represent 50 mm of rainfall. Draw your vertical axis according to the scale you have devised.

TABLE 1 Mean monthly rainfall for the years 1871 to 2016, Cardwell, Queensland

Statistics	Jan.	Feb.	Mar.	Apr.	May	Jun.	Jul.	Aug.	Sep.	Oct.	Nov.	Dec.
Mean rainfall (mm) for years 1871 to 2016	438.5	465.9	400	208.6	94.7	47	32.4	29.2	38.5	54.4	115.2	193.5

Source: © Bureau of Meteorology

Step 2

Decide on the width and spacing of the columns and draw your horizontal axis to fit. Ensure that each column is the same width.

Step 3

For each column, mark the meeting point of the two pieces of information with a dot, then use your ruler to neatly complete the column. Shade it in using colour.

Step 4

Label the vertical and horizontal axes and give the graph a title. Include a key if necessary.

Step 5

Provide the source beneath your graph, to enable the reader to locate the source data if they wish.

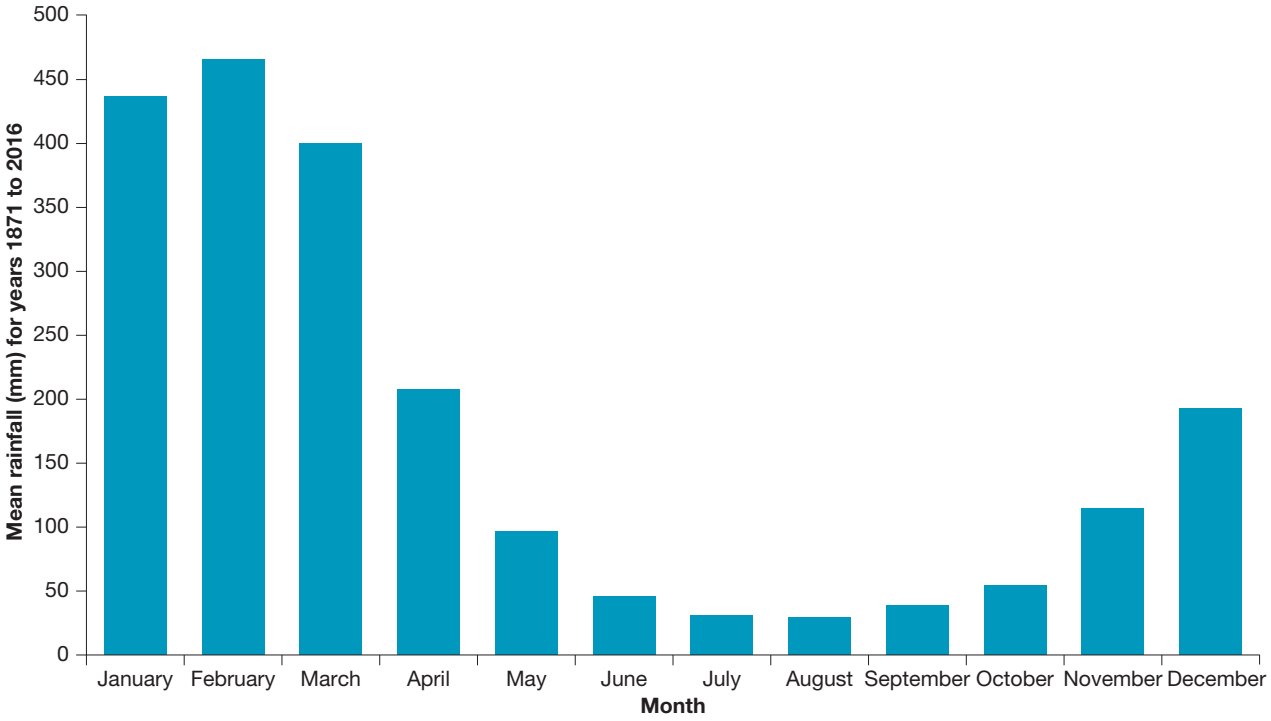

FIGURE 3 Mean monthly rainfall for the years 1871 to 2016, Cardwell, Queensland

Source: © Bureau of Meteorology

on Resources

eWorkbook SkillBuilder — Creating a simple column or bar graph (ewbk-4636)

Interactivity Skillbuilder — Creating a simple column graph (int-3135)

1.8.3 Let me do it

Complete the following activities to practise this skill.

1.8 ACTIVITIES

1. Using the data in table 2, construct your own graph of average monthly rainfall for Innisfail, Queensland.

TABLE 2 Mean rainfall (mm) for the years 1881 to 2016, Innisfail, Queensland

Statistics	Jan.	Feb.	Mar.	Apr.	May	Jun.	Jul.	Aug.	Sep.	Oct.	Nov.	Dec.
Mean rainfall (mm) for years 188 1 to 2016	507.3	590.1	662.2	456.3	302.2	189	137.6	116.9	86.1	87.7	157.9	262.6

2. Once you have constructed your graph, apply the skills you have learned in this SkillBuilder to answer the following questions.
   a. Which month has the most rainfall?
   b. Which month is the driest?
   c. Imagine you are a filmmaker, planning to film on location in Innisfail for three months. As rain would cause problems for your filming schedule, which months would be best for your requirements?

Checklist

I have:
- ruled axes
- labelled axes
- a space between each column
- included a title
- included the source of information.

SkillBuilder — Drawing a line graph

1.9 Tell me

What is a line graph?

A line graph displays information as a series of points on a graph that are joined to form a line. Line graphs are very useful to show change over time. They can show a single set of data, or they can show multiple sets, which enables us to compare similarities and differences between two sets of data at a glance.

How are line graphs useful?

Line graphs are very useful to show change over time. They can show a single set of data, or they can show multiple sets based on a common theme such as water use in the Murray–Darling Basin compared to water use in South Australia (see figure 1). This enables us to compare similarities and differences between two sets of data at a glance.

A good line graph has:

- been drawn in pencil
- an appropriate scale to show the data clearly
- labelled axes
- small dots joined by a line to make a smooth curve
- a legend, if necessary
- a clear and accurate title that explains the purpose of the graph
- the source of the data.

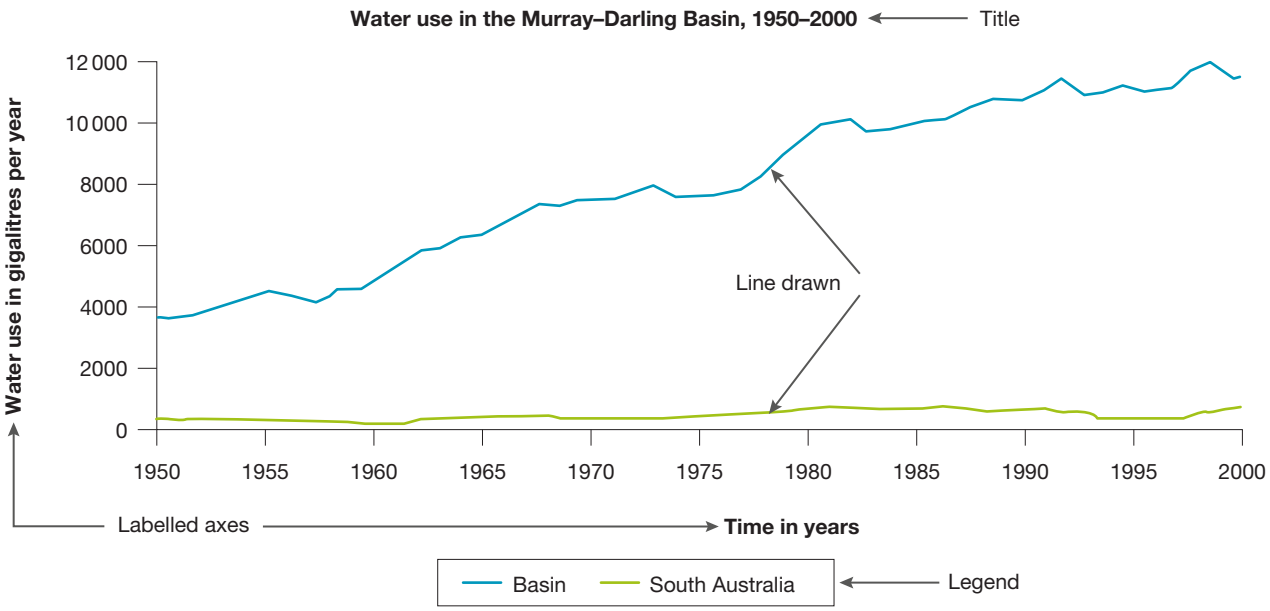

FIGURE 1 Water use in the Murray–Darling Basin

Source: © Department of Environment, Water and Natural Resources, South Australia Government ← Source

What is the application of line graphs in science?

Line graphs are very useful in science to show change over time for continuous data such as the increase in temperature when heating water with a Bunsen burner. Line graphs can show a single or multiple sets of data, which allows comparison and trends in data to be observed.

1.9.2 Show me

How to complete a line graph

Materials

- data
- graph paper
- a pencil
- a ruler

Model

TABLE 1 Use of rainwater tanks by household, 2001–2010

Year	Use of rainwater tanks by household (%)
2001	16
2004	17
2007	19
2010	26

Source: © Australian Bureau of Statistics

Method

Step 1

Select the data you wish to compare or interpret (table 1).

Draw a horizontal and vertical axis using a ruler.

Evenly space and then label the years along the horizontal axis. Look carefully at your range of data and work out appropriate increments for the vertical axis, then evenly space and label this information on the axis. Start at zero where the axes join. For the table 1 data, an increment of 5 percentage points would be appropriate.

Step 2

Label the X and Y axes. In this case, the X axis would be labelled ‘Year', and the Y axis would be labelled ‘Percentage'.

Plot the statistics. Draw a dot at the point where the year on the horizontal axis meets the relevant position on the vertical axis. Once you have plotted all the statistics, join the dots. This can be done freehand or using a ruler.

Step 3

Add a title and a source to the graph.

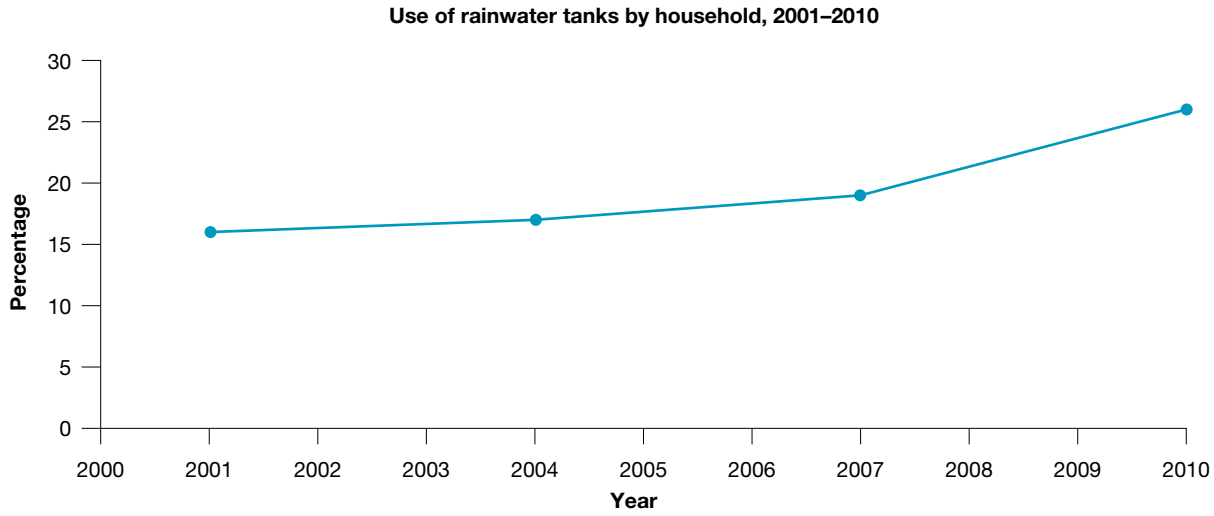

FIGURE 2 Use of rainwater tanks by household, 2001–2010

Source: © Australian Bureau of Statistics

on Resources

eWorkbook SkillBuilder — Drawing a line graph (ewbk-4638)

Interactivity Skillbuilder — Drawing a line graph (int-3131)

1.9.3 Let me do it

Complete the following activities to practise this skill.

1.9 ACTIVITIES

1. Use the data in table 2 to create a line graph. Use the checklist to ensure you cover all aspects of the task.

TABLE 2 Daily residential water consumption for South Australia

Year	Daily residential water consumption (litres)
2001	539
2002	502
2003	532
2004	460
2005	465
2006	440
2007	413
2008	410
2009	395

Source: SA Water, Annual Reports

2. Based on what you have learned in this SkillBuilder and referring to your graph, apply your skills to answer the following questions.
   a. In which year is water consumption lowest?
   b. Describe the pattern shown by the graph.
   c. What reasons might explain the changes from 2001 to 2009?
   d. When water restrictions were lifted in 2011, predict what happened to water consumption.

e. If the government made every household adopt water saving measures in 2022, what might happen to water consumption?
f. Find statistics for water consumption for your area and compare these to another area.
g. Explain how useful the graph was in helping you understand the changes that occurred to water consumption in South Australia compared to reading a table of figures.

Checklist

I have:

- labelled the axes
- provided a clear title and source
- plotted the data accurately
- joined the points with a smooth line.

SkillBuilder — Using a spreadsheet

1.13.1 Tell me

How do you use a spreadsheet to record, analyse and graph your results?

Spreadsheets, through programs such as Excel, provide very powerful ways to identify trends and patterns in your data. They allow for data to be recorded in cells to format tables, and allow for the quick analysis of data and creation of different types of graphs.

Why is it important to use spreadsheets?

Spreadsheets are a way of effectively recording data gathered during science investigations. This data can then be represented as a graph in the spreadsheet to show results and trends. These graphs make the results more easily understood and analysed.

What is the application of spreadsheets in science?

Spreadsheets are used in science applications to record and analyse large amounts of data. This data is often recorded from various types of electronic probes such as temperature, mass or pressure probes. Spreadsheets are used in the medical field to record patient data and show it graphically. Many industrial processes are also continually monitored and the readings recorded in a spreadsheet.

1.13.2 Show me

How do we use a spreadsheet?

eles-4230

Materials

- some data from an investigation or from another secondary source
- a spreadsheet

Method

Step 1

Change the title of your spreadsheet by selecting the tab at the bottom of the spreadsheet labelled ‘Sheet 1’.

Step 2

Decide on the titles for the rows (1, 2, 3 etc.) and columns (A, B, C etc.) of your spreadsheet.

Step 3

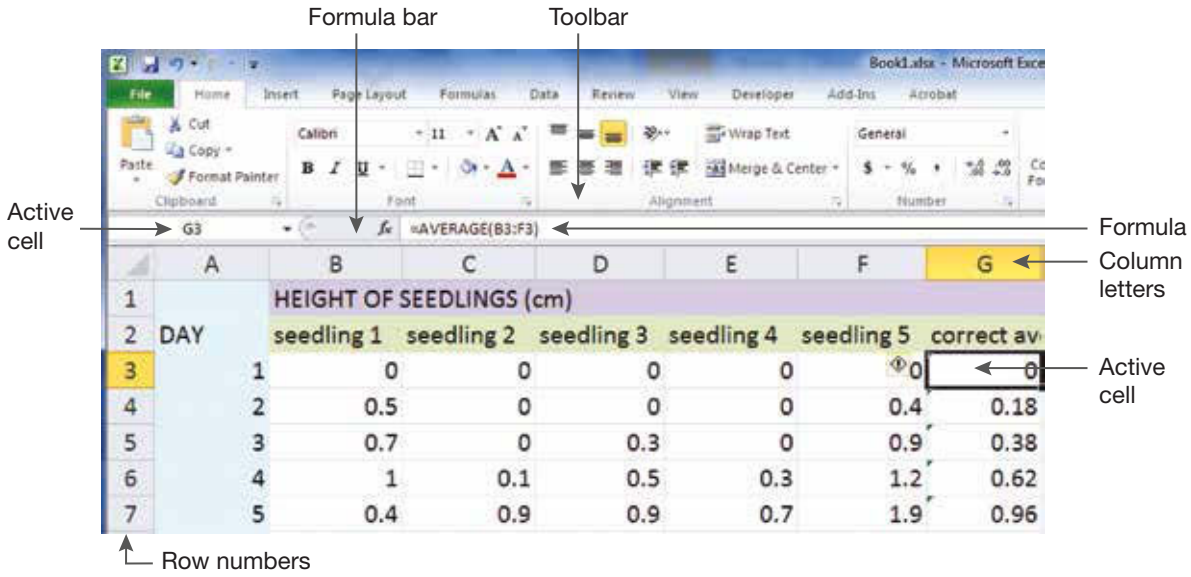

Transfer your data into the spreadsheet.

int-8160

Step 4

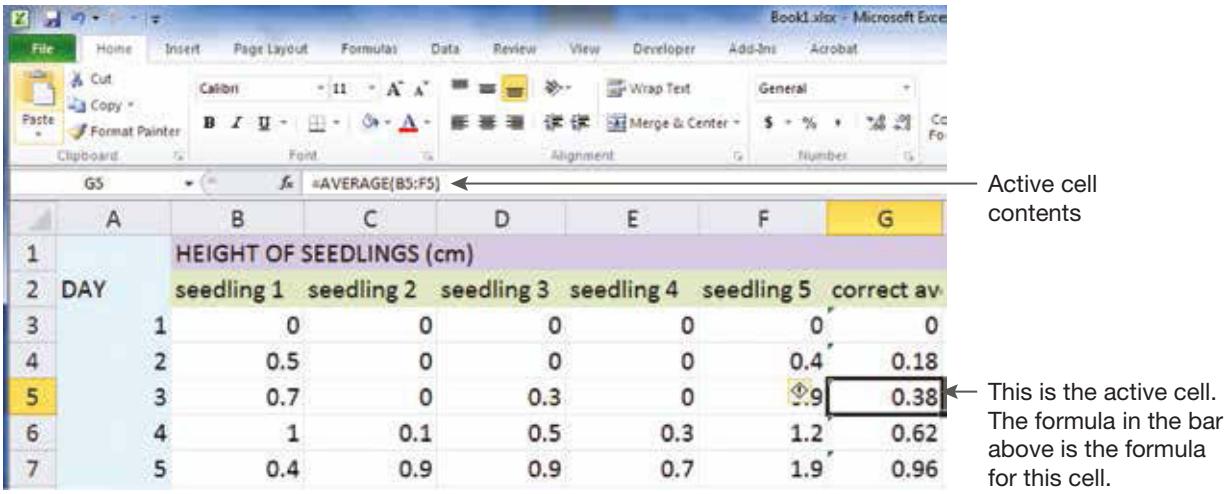

If you want to do calculations on the data in a spreadsheet, you need to enter a formula. In most spreadsheet programs, a formula starts with an equal sign (=). If you want the total of cell A2 and cell B2 to appear in cell C2, you would type the formula '=A2+B2' in cell C2, and then press the *Enter* key. If you want to calculate the average of a set of cells, for example, cells B5, C5, D5, E5 and F5, you would type =AVERAGE(B5:F5)

There are many other formulae that can be used, depending on your requirement.

The symbols used for mathematical operations in spreadsheets are:

+ for addition

– for subtraction

* for multiplication

/ for division.

Step 5

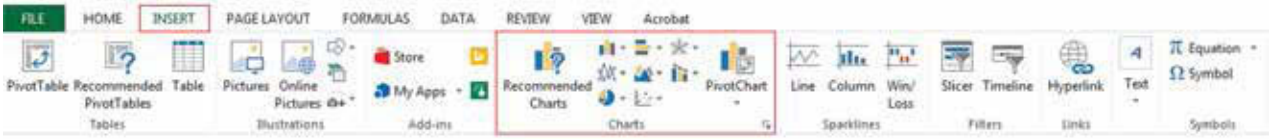

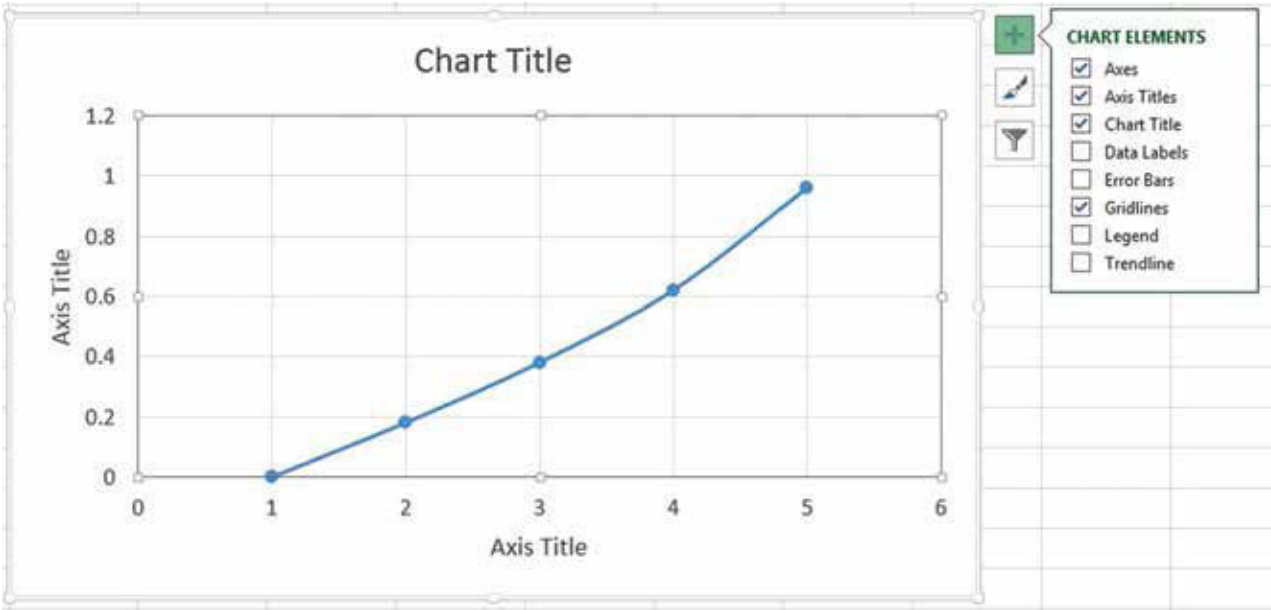

Create graphs by selecting the data, then clicking on *Insert* and the type of graph you want to produce. Once the graph has been created use the *Layout* tab to add axis labels and a title for your graph.

on Resources

Interactivity	Using a spreadsheet (int-8160)
eWorkbook	SkillBuilder — Using a spreadsheet (ewbk-6573)

1.13.3 Let me do it

Complete the following activities to practise this skill.

1.13 ACTIVITIES

1.

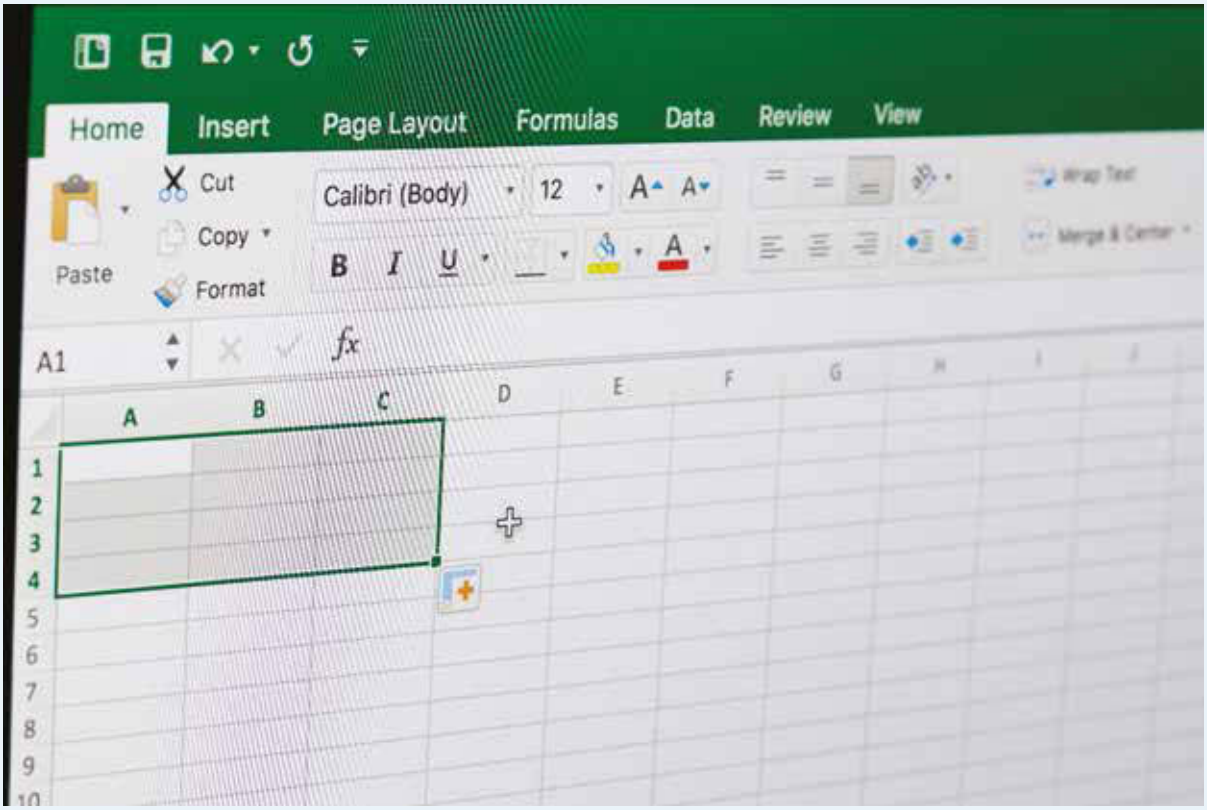

Observe the photo of a spreadsheet provided and answer the following questions.

   a. How many rows are selected in the spreadsheet?
   b. How many columns are selected in the spreadsheet?
   c. What is the name of the label of the cell in the top left-hand corner of the spreadsheet?
2. Rewrite the steps that follow to show how you could insert a graph into a spreadsheet.
   a. Select the type of graph you wish to use.
   b. Select the insert tab at the top of the spreadsheet.
   c. Follow the prompts to label the graph and write a title.
   d. Select the data in the rows and columns of the spreadsheet you want to graph.
3. Decide if the following statements are true or false.
   a. In most spreadsheet programs, a mathematical formula starts with an equals sign (=).
   b. If you want the total of cell A1 and cell A2 to appear in cell A3, you would type the formula '=A1+A2' in cell A3, and then press the *Enter* key.
   c. To change the title of your spreadsheet, select the tab at the top of the spreadsheet labelled 'Insert' and type your own title.

Checklist

I have:

- labelled the rows and columns and the name of my spreadsheet
- inserted a formula into my spreadsheet
- inserted a graph into my spreadsheet
- labelled the graph and provided a title for it.

2 Getting into genes

LEARNING SEQUENCE

2.1 Overview 64
2.2 Chromosomes, genes and DNA 67
2.3 Discovering the structure of DNA 77
2.4 Unlocking the DNA code 83
2.5 Changing the code through mutations 94
2.6 Exploring patterns in the genome and genetic sequences 101
2.7 Dividing to multiply through cell division 110
2.8 Passing on genes to the next generation 121
2.9 Punnett squares and predicting inheritance 130
2.10 Interpreting pedigree charts 139
2.11 Exposing your genes through genetic testing 146
2.12 Biotechnological tools to edit the genome 155
2.13 Interwoven stories of DNA and the genome 163
2.14 Thinking tools — Priority grids 171
2.15 Project — The gene lab 173
2.16 Review 174

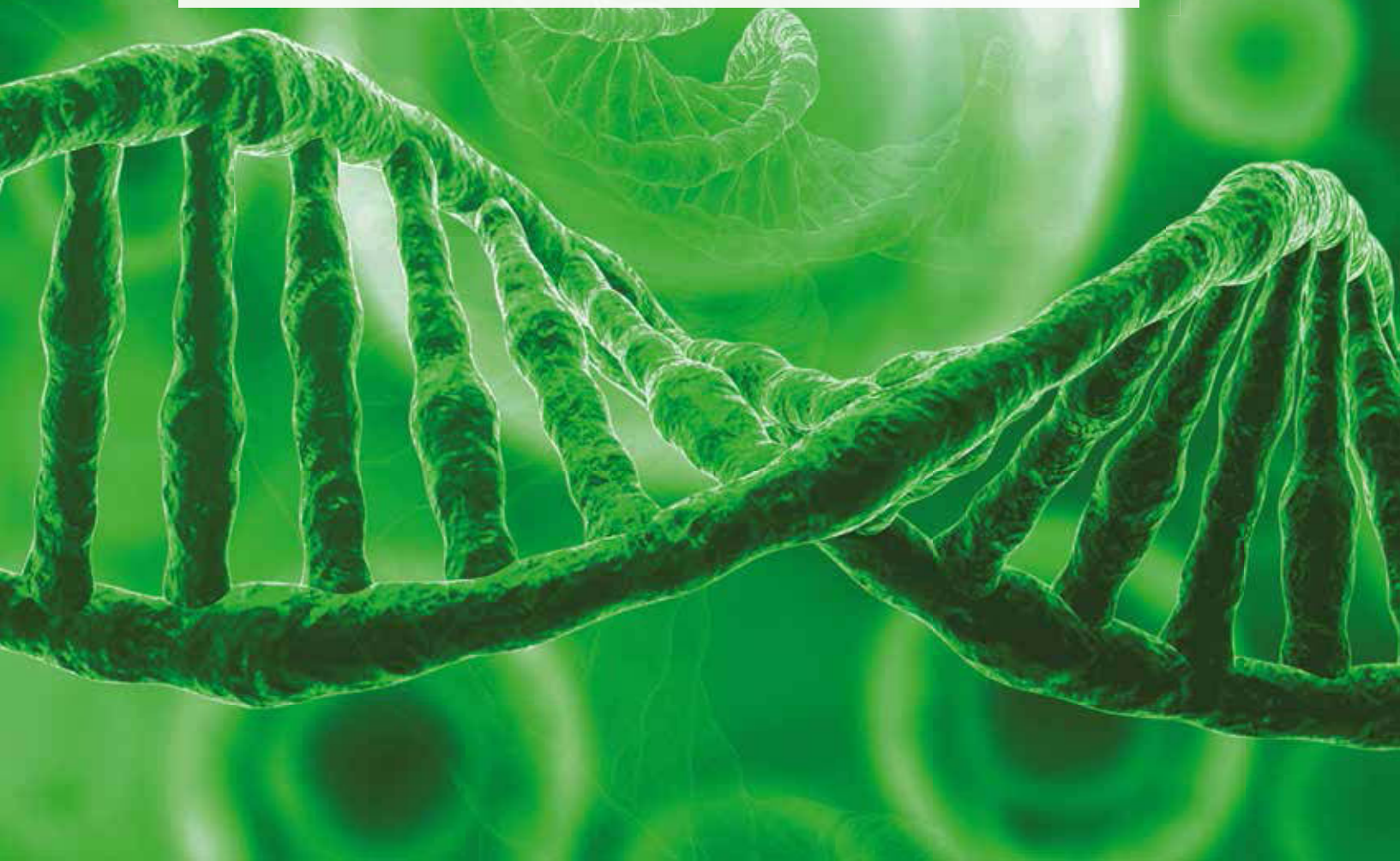

2.1 Overview

Numerous **videos** and **interactivities** are embedded just where you need them, at the point of learning, in your learnON title at www.jacplus.com.au. They will help you to learn the content and concepts covered in this topic.

2.1.1 Introduction

Have you noticed anything similar about yourself and other members of your family? If you are genetically related, you share not only some similar characteristics, but also similar DNA (deoxyribonucleic acid). This molecule links your family generations genetically together. Patterns also exist in the way these characteristics are inherited. Many traits are inherited between generations, such as colourblindness (as seen in figure 2.1), hair colour and even the shape of your hairline.

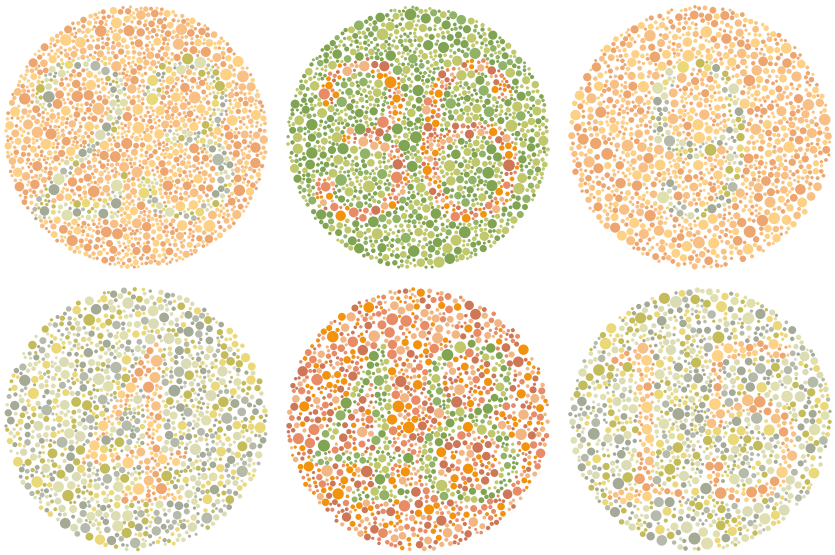

FIGURE 2.1 Can you read each of the numbers? This test is known as the Ishihara test, which examines colourblindness, a genetically inherited trait that is more common in males.

Did you know that the nucleus of each of your body cells contains identical DNA? Even though the cells of your stomach look and function very differently from those in your eyes, nails and skin, they all share the same DNA. Sections of DNA that provide instructions for our traits are called genes. Like a light switch, these can be switched on or off. For example, the genes that are responsible for your eye colour do not need to be switched on in the cells of your stomach!

Increasingly, the knowledge gained from research is modifying some of our theories about how DNA is inherited. For example, research is suggesting that some of an organism's experiences and lifestyle choices can lead to a change in which genes are switched on or off — and that this change can be inherited by their next generation.

Our ability to control and analyse DNA is rapidly advancing — not just for medical treatments, but in creating genetically modified organisms. Technologies are also being developed that can edit an organism's genome!

In this topic, you will gain and understand of the relationship between your DNA and your genes, and how these are inherited across generations.

on Resources

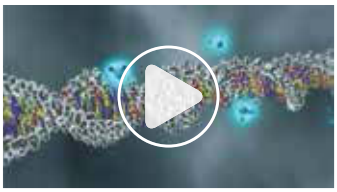

Video eLesson Epigenetics — switching genes on and off (eles-4210)

Watch this video to observe an animation showing the tagging of DNA through epigenetics. This tagging, which can be influenced by the environment, involves different molecules binding to the DNA to turn different genes on or off.

2.1.2 Think about genes

1. Do you have a Darwin's point?
2. Why don't hairs grow on stomach linings?
3. What do monks, peas, mathematics and genes have in common?
4. What do Xs and Ys have to do with sex?
5. What do telomeres have to do with ageing?
6. How can you get bacteria to produce human insulin?
7. Why doesn't the number of chromosomes double with each generation?
8. Do all my family have the same blood type?
9. Are mutations always bad news?
10. What's this about 'jumping genes'?
11. Designer babies — should we or shouldn't we?
12. What does CRISPR have to do with editing your genome?
13. Who owns information about your DNA?

2.1.3 Science inquiry

elog-0691

INVESTIGATION 2.1

Do you fit into your genes or do they fit into you?

Aim

To observe the inheritance of traits across generations and make predictions

Materials

- pen
- paper
- collection of photographs of members of your family (or a group member's family)

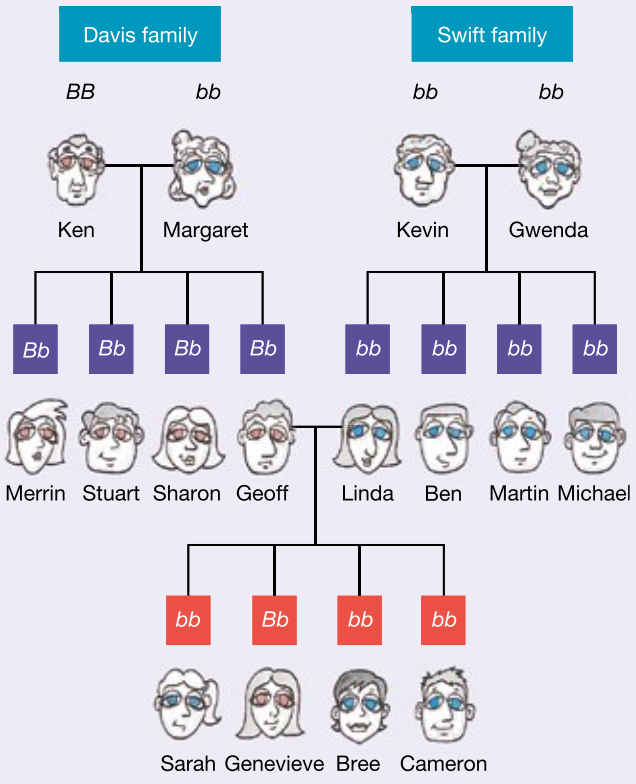

PART A: Focusing on eye colour

Method

In your team, carefully observe the figure provided showing the Davis and Swift families and share your observations.

Results

Construct a table and record any observations you made.

Discussion

1. If the following couples had another child, suggest what their eye colour may be and give a reason for your suggestion.
   a. Ken and Margaret Davis
   b. Kevin and Gwenda Swift
   c. Geoff and Linda Davis
2. Suggest a reason Geoff (with brown eyes) and Linda (blue eyes) had brown-eyed and blue-eyed children, whereas Ken (with brown eyes) and Margaret (blue eyes) had only children with brown eyes.
3. Martin Swift's fiancée, Justine, has blue eyes, but both of her parents have brown eyes. If Justine and Martin have children together, what colour eyes do you think may be possible? Discuss reasons for your response.

PART B: Focusing on family photos

Method

1. In pairs, select one team member to bring to school a collection of photographs of as many individuals from their family as they can.
2. Carefully observe each photograph of the family members, looking for similarities.

Results

Construct a table with the family features that you have observed and indicate which family members have these features.

Discussion

1. Can you identify any patterns or make any interesting suggestions about these observations? If so, discuss and record these.
2. Discuss which characteristics may be passed from parent to child and which may not.
3. Make a summary of your discussion to share with other teams. Add any other interesting points from these discussions to your team summary.

PART C: Focusing on your thoughts

Method

1. Conduct some research on each of the following topics:
   a. Because June and Frank have five sons, the chance of their next child being a daughter is increased.
   b. People who have committed very violent crimes should be sterilised because their children will also be violent.
   c. Parents should be allowed access to technologies that enable them to select the gender and specific characteristics of their children.
   d. Technologies that alter the gametes (sperm and ova) should be illegal.
2. Discuss each of the issues with your group and answer the discussion questions provided.

Results

Write a summary of your findings (both your own and your classmates).

Discussion

For each of the scenarios listed, state whether you agree, disagree or don't know. Justify your responses, providing clear reasoning for your answer.

Conclusion (for parts A, B and C)

Summarise your findings from the three activities, outlining your understanding of patterns of inheritance and issues and debates around genetics.

Extension activity

As a class, conduct a class debate on the different issues in Part C. Place some students on the 'for' side and some on the 'against' side, with each group outlining reasons and arguments for the debate.

on Resources

eWorkbooks	Topic 2 eWorkbook (ewbk-5322) Starter activity (ewbk-5324) Student learning matrix (ewbk-5326)
Practical investigation eLogbook	Topic 2 Practical investigation eLogbook (elog-0689)
learnon	Access and answer an online Pre-test and receive **immediate corrective feedback** and **fully worked solutions** for all questions.

2.2 Chromosomes, genes and DNA

LEARNING INTENTION

At the end of this subtopic you will be able to describe the relationship between DNA, genes, chromosomes, nuclei and cells and distinguish between different types of cells and chromosomes.

2.2.1 Cells

We are living organisms. The key distinguishing feature of all living things is that they are cellular — comprised of basic biological units known as **cells**.

The human body is made up of trillions of cells, allowing us to have amazing complexity. Some organisms are much simpler. Organisms such as amoeba, for example, are only made up of a single cell.

The cells that make up humans and other animals differ in their structure and function. Some different types of cells include:

- skin cells
- stem cells
- blood cells
- nerve cells
- fat cells
- muscle cells.

With the exception of sex cells, all of the cells within an organism contain identical DNA in their nuclei.

cell the smallest unit of life and the building blocks of living things

deoxyribonucleic acid (DNA) a substance found in all living things that contains its genetic information

nucleus roundish structure inside a cell that contains DNA and acts as the control centre for the cell

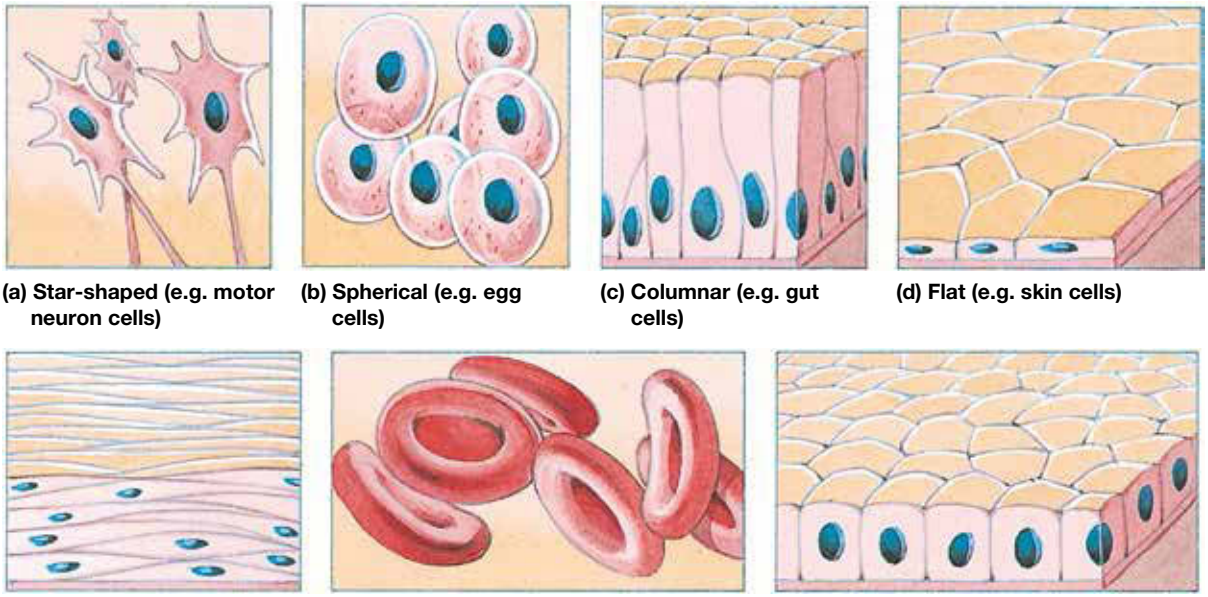

FIGURE 2.2 Cells in the body differ in structure and function

(a) Star-shaped (e.g. motor neuron cells) **(b) Spherical (e.g. egg cells)** **(c) Columnar (e.g. gut cells)** **(d) Flat (e.g. skin cells)**

(e) Elongated (e.g. human smooth muscle cells) **(f) Disc-shaped (e.g. human red blood cells)** **(g) Cuboidal (e.g. human kidney cells)**

2.2.2 DNA

Where did you get those pointed ears, big nose or long toes from? Features or traits that are inherited are passed from one generation to the next in the form of a genetic code. This code is written in a molecule called **deoxyribonucleic acid (DNA)** and is located within the **nucleus** of your cells.

int-5870

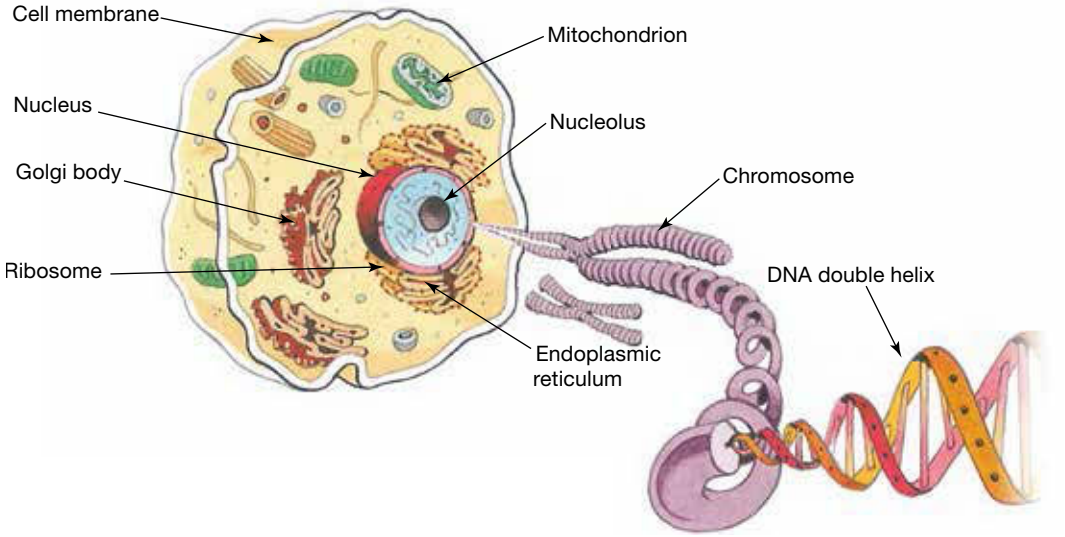

FIGURE 2.3 DNA is found in the nucleus of cells. Prior to cell division, it coils up into structures that, when stained, can be seen with a microscope. These structures are called chromosomes.

Most of your body cells contain all of the genetic instructions needed to make another you. Your DNA, however, is more than just a genetic blueprint of instructions; it is also a unique 'ID tag' and an ancient 'book' that holds secrets both from your ancestral past and for your possible futures.

The structure of DNA will be further explored in subtopic 2.3.

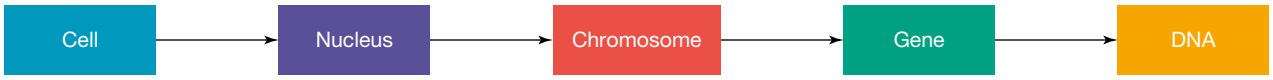

FIGURE 2.4 The hierarchical relationship between cells, nuclei, chromosomes, genes and DNA

2.2.3 Genes

Each genetic instruction that codes for a particular trait (for example, shape of the ear lobe, blood group or eye colour) is called a **gene**. Genes contain the instructions for making a particular polypeptide (protein). Genes are made up of specific segments of DNA and are organised into larger structures called chromosomes, which are located within the nucleus of the cell.

The location of a gene on a specific chromosome is called its **locus**. Genes that are located on the same chromosome are described as being linked.

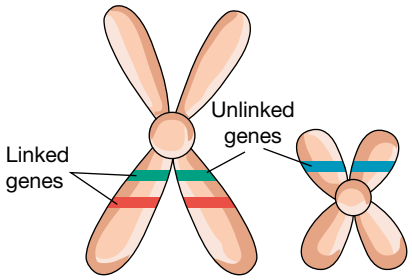

FIGURE 2.5 Linked genes and unlinked genes

2.2.4 Chromosomes

Prior to cell division your DNA replicates itself, and this long double-stranded molecule (2 to 3 metres) bunches itself up into 46 little packages called **chromosomes**. They are called chromosomes (*chromo* = 'coloured' + *some* = 'body') because scientists often stain them with various dyes so that they are easier to see.

Chromosomes are only visible when a cell is about to divide or is in the process of dividing. When your cells are not dividing, chromosomes are not visible because the coils are unwound and the DNA is spread throughout the nucleus.

gene segment of a DNA molecule with a coded set of instructions in its base sequence for a specific protein product; when expressed, may determine the characteristics of an organism

locus position occupied by a gene on a chromosome

chromosomes tiny thread-like structures inside the nucleus of a cell that contain the DNA that carries genetic information

ewbk-5346

int-8123

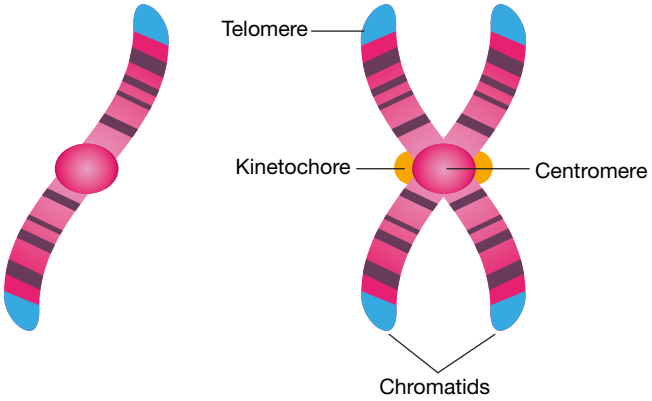

FIGURE 2.6 The structure of a chromosome. The chromosome may be in an unreplicated or replicated form.

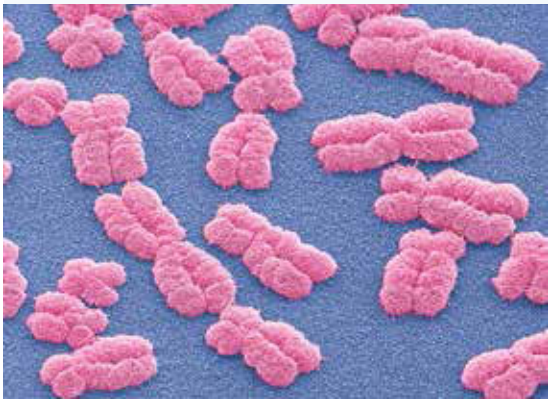

FIGURE 2.7 Scanning electron micrograph showing double-stranded chromosomes

Chromosomes have various structures that are present in both replicated and non-replicated forms. The **centromere** is a region in which sister chromatids and the short and long arms of chromosomes are attached. The **telomere** is the cap on the end of each chromosome. The **kinetochore** is a region associated with the centromere that is important in cell division. When chromosomes are replicated and appear in the 'X' shape, the two parts of the chromosome are each referred to as a **chromatid** or, more specifically, **sister chromatids**.

Chromosomes — more than one type

Chromosomes can be divided into two main types: **autosomes** and **sex chromosomes**.

X chromosomes and Y chromosomes are two types of sex chromosomes.

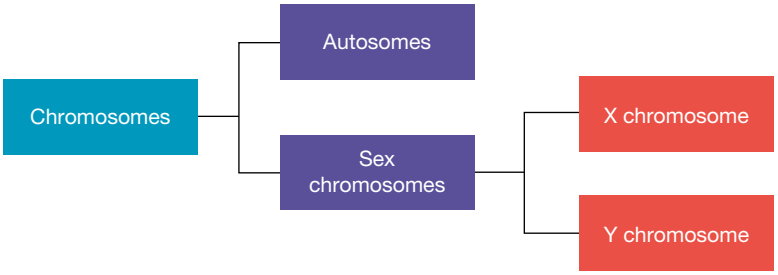

FIGURE 2.8 Exploring the types of chromosomes

Autosomes

Of the 46 chromosomes in your **somatic cells**, 44 are present in both males and females and can be matched into 22 pairs on the basis of their relative size, position of centromere and stained banding patterns. These are called autosomes. They are numbered from 1 to 22 on the basis of their size: chromosome 1 being the largest of the autosomes and chromosome 22 the smallest (see figure 2.9).

The members of each matching pair of chromosomes are described as being **homologous** (these matching pairs can be seen in figure 2.12). Those that don't match are called non-homologous. For example, two number 21 chromosomes would be referred to as homologous, but a number 21 chromosome and a number 11 chromosome would be non-homologous.

centromere a section of a chromosome that links sister chromatids

telomere a cap of DNA on the tip of a chromosome that enables DNA to be replicated safely without losing valuable information

kinetochore a region on a chromosome associated with cell division

chromatid one identical half of a replicated chromosome

sister chromatids identical chromatids on a replicated chromosome

autosomes non-sex chromosomes

sex chromosomes chromosomes that determine the sex of an organism

somatic cells cells of the body that are not sex cells

homologous chromosomes with matching centromeres, gene locations, sizes and banding patterns

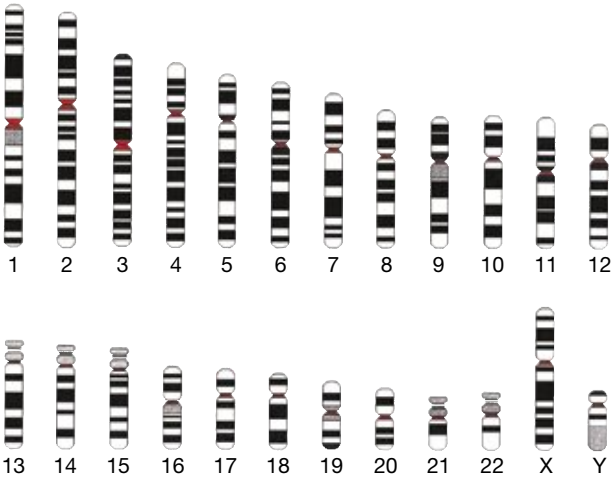

FIGURE 2.9 Human chromosomes in order of size with banding patterns and centromere

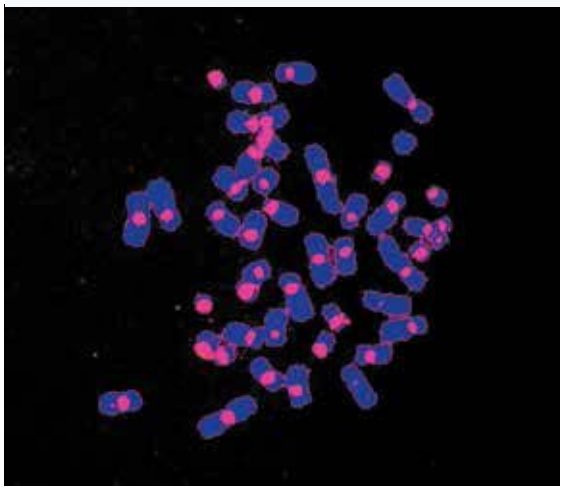

FIGURE 2.10 Fluorescent-dyed chromosomes showing stained centromere

Sex chromosomes

The two remaining chromosomes are the sex chromosomes. In humans, these differ between males and females. Females possess a pair of X chromosomes (XX) and males have an X chromosome and a Y chromosome (XY). The sex chromosomes are important in determining an individual's sex (whether they are male or a female), as shown in figure 2.11.

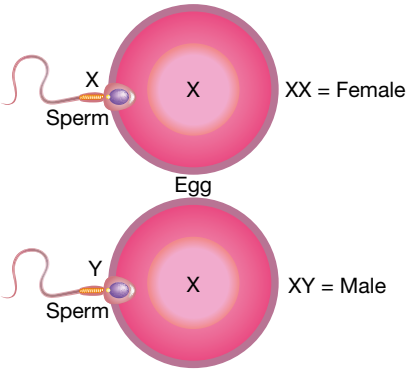

FIGURE 2.11 The combination of sex chromosomes from the sperm and egg determines the sex of an individual.

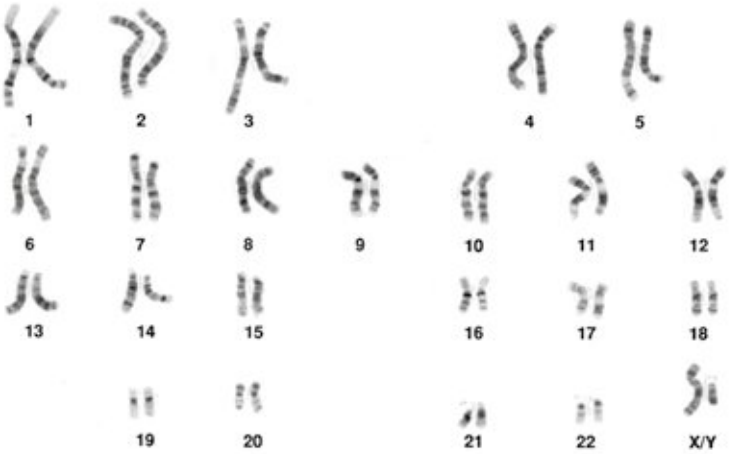

FIGURE 2.12 A human male karyotype

2.2.5 Chromosome patterns — karyotypes

Differences between the chromosome pair size, shape and banding can be used to distinguish them from each other. Scientists use these differences to construct a **karyotype**, as seen in figure 2.12. Cells about to divide are treated and stained, mounted on slides for viewing, and photographed.

These photographs are cut up and rearranged into pictures that show the chromosomes in matching pairs in order of size from largest to smallest. Karyotyping can reveal a variety of chromosomal disorders such as Down syndrome and Turner syndrome.

The sex of an individual can also be determined using karyotyping. In humans, females possess two similarly sized X sex chromosomes. In males, however, their sex chromosomes are not matching — they possess an X chromosome and a smaller Y chromosome. In figure 2.12, the individual is male.

karyotype an image that orders chromosomes based on their size

EXTENSION: Too many or too few?

Sometimes a genetic mistake or mutation can occur that results in more or less of a particular type of chromosome. Down syndrome is an example of a **trisomy** mutation in which there are three number 21 chromosomes instead of two. Turner syndrome is an example of a **monosomy** mutation that results in only one sex chromosome (XO).

TABLE 2.1 Some examples of chromosome changes and approximate incidence rates

Chromosome change	Resulting syndrome	Approximate incidence rate
Addition: whole chromosome		
Extra number 21 (47, +21)	Down syndrome	1/700 live births
Extra number 18 (47, +18)	Edwards syndrome	1/3000 live births
Extra number 13 (47, +13)	Patau syndrome	1/5000 live births
Extra sex chromosome (47, XXY)	Klinefelter syndrome	1/1000 male births
Extra Y chromosome (47, XYY)	N/A	1/1000 male births
Deletion: whole chromosome		
Missing sex chromosome (46, XO)	Turner syndrome	1/5000 female births
Deletion: part chromosome		
Missing part of number 4	Wolf–Hirschhorn syndrome	1/50 000 live births
Missing part of number 5	Cri-du-chat syndrome	1/10 000 live births

on Resources

Weblink Karyotype

2.2.6 Types of cells and cell division

All cells come from pre-existing cells. Cell division is a vital process in which replicated chromosomes are divided to form new cells.

Mitosis and meiosis are two types of cell division involved in cell production. The two types of cells produced are **gametes** (or sex cells) and somatic cells (body cells).

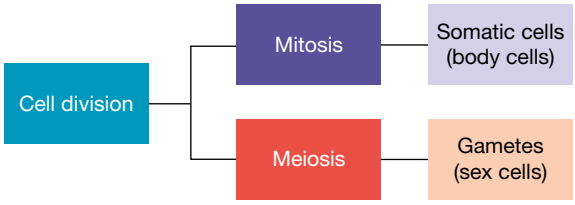

FIGURE 2.13 Examining cell division and the types of cells produced

Somatic cells

Mitosis is the type of cell division used to produce new cells that your body requires for replacement, growth and repair. The cells produced are identical to each other and to the original cell, with the same number of chromosomes. Mitosis will be further examined in section 2.7.3.

trisomy a condition where there are three copies of a particular chromosome instead of two

monosomy a condition where there is only one copy of a particular chromosome instead of two

gametes reproductive or sex cells such as sperm or ova

mitosis cell division process that results in new genetically identical cells with the same number of chromosomes as the original cell

Cells of your body that are not your sex cells are often referred to as body cells or somatic cells. With the exception of your red blood cells (which lose their nucleus when mature so they can carry more oxygen), all of your somatic cells contain chromosomes in pairs within their nucleus. Humans have 23 pairs.

Sex cells

Meiosis is the type of cell division used to produce sex cells (or gametes). **Ova** (singular ovum) and **sperm** are two types of gametes, seen in females and males respectively.

Meiosis results in the chromosome number being halved, so instead of pairs of chromosomes in each resulting cell, only one chromosome comes from each pair. Cells with one of every chromosome are referred to as **haploid**.

Genetic variation can increase the survival of a species. Meiosis contributes to this. The cells that are produced by this type of cell division are different from each other and from the original 'parent' cell. The random mixing of gametes produced by meiosis also contributes to variation within the species. Meiosis will be further examined in section 2.7.4.

Mixing gametes together

The genetic information that you received from your mother was packaged into 23 chromosomes in the nucleus of her egg cell (ovum). Your father's genetic information was packaged into 23 chromosomes in the nucleus of the sperm that fertilised your mother's egg cell.

When these gametes fused together at **fertilisation**, the resulting **zygote** contained 23 pairs of chromosomes (one pair from each parent) — a total of 46 chromosomes.

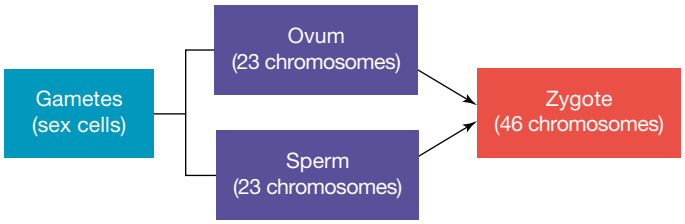

FIGURE 2.14 Meiosis leads to the formation of gametes, which come together during fertilisation.

meiosis cell division process that results in new cells with half the number of chromosomes of the original cell

ova female reproductive cells or eggs

sperm male reproductive cell

haploid the possession of one copy of each chromosome in a cell

fertilisation penetration of the ovum by a sperm

zygote a cell formed by the fusion of male and female reproductive cells

telomerase an enzyme involved in maintaining and repairing a telomere

SCIENCE AS A HUMAN ENDEAVOUR: Has the secret of age reversal been discovered?

In the 1970s, Tasmanian-born scientist Dr Elizabeth Blackburn made a discovery that contributed to our understanding of how cells age and die. She showed how the presence of a cap of DNA called a telomere on the tip of the chromosome enabled DNA to be replicated safely without losing valuable information in the rest of the chromosome. Each time the cell divides, however, these telomeres shorten. When the telomeres drop below a certain length, the cell stops dividing and dies. This is a normal part of ageing.

Blackburn and her colleagues later discovered an enzyme, **telomerase**, that was involved in maintaining and repairing telomeres. In 2009, Blackburn and her colleagues were awarded the Nobel Prize in Physiology and Medicine for their work on how chromosomes are protected by telomeres and the enzyme telomerase.

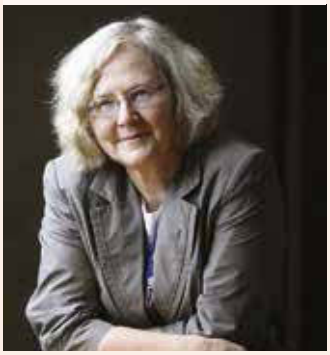

FIGURE 2.15 Dr Elizabeth Blackburn

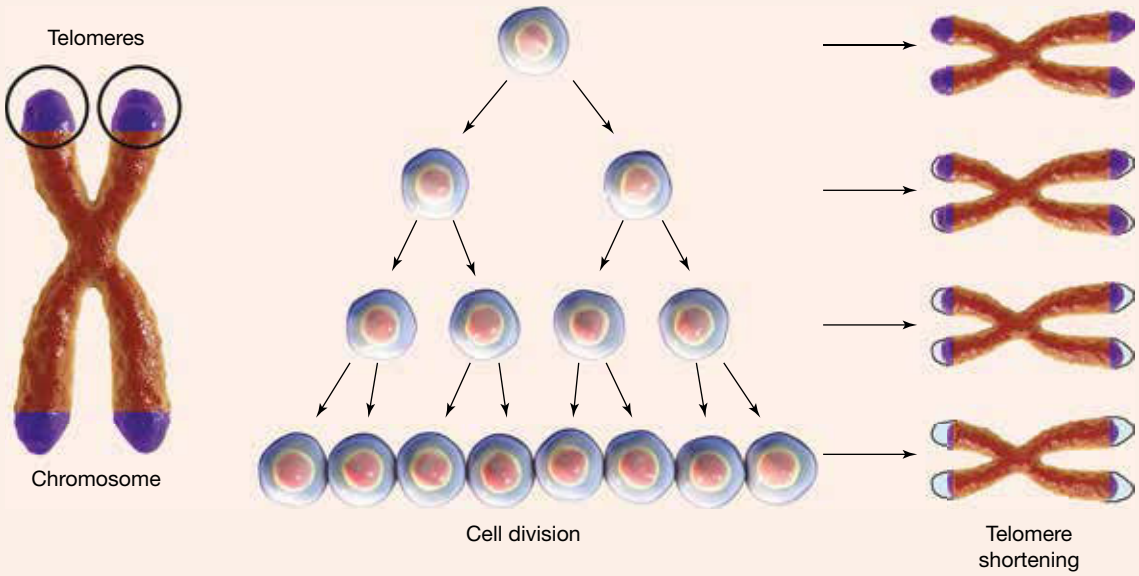

FIGURE 2.16 The telomeres shorten during mitosis, the cell division that produces somatic cells.

DISCUSSION

Other scientists are now involved in finding out more about the exciting possibilities that our understanding of this telomeres process may open up. In 2010, for example, Mariela Jaskelioff and her colleagues in America genetically engineered mice with short telomeres and inactive telomerase to see what would happen when they turned this enzyme back on. Their results showed that after four weeks, new brain cells were developing and tissue in several organs had regenerated — and the mice were living longer. If this happens in mice, what might future research suggest for humans?

elog-0693

INVESTIGATION 2.2

Extracting DNA

Aim

To extract DNA from ground wheatgerm

Materials

- 1 teaspoon of finely ground wheatgerm
- 14 mL of isopropyl alcohol (or equivalent)
- 1 mL of liquid detergent
- 20 mL of hot tap water (50–60 °C)
- test tube
- measuring cylinders
- rubber stopper
- test tube rack
- Pasteur pipette and bulb
- glass stirring rod

Method

1. Construct a table in results, allowing room for observations in the form of a diagram.
2. Add the wheatgerm and hot water to a test tube. Twist the stopper in and shake for 3 minutes.
3. Add 1 mL of detergent and mix gently with the glass rod for about 5 minutes. Do not create foam. (If you do create foam, suck it out with the Pasteur pipette.)
4. Tilt the tube at an angle and slowly pour in the alcohol so that it sits at the bottom.
5. Collect the DNA with the glass rod. Feel it with your fingers and make your final observations.

Results

Note down and sketch your observations in a table:

a. immediately after adding the alcohol
b. at 3- and 15-minute intervals
c. after you have collected and removed the DNA.

Discussion

1. What colour did you expect DNA to be? Why do you think it was the colour that you observed?
2. How could you confirm that it really was DNA? Relate your response to scientific knowledge (remember to reference your secondary information).
3. Why do you think detergent needed to be added?
4. Suggest improvements to the experimental design.

Conclusion

Summarise your findings, relating them to your aim.

on Resources

eWorkbook Genes and chromosomes (ewbk-5348)

assesson Additional automatically marked question sets

2.2 Exercise

learnon

To answer questions online and to receive **immediate feedback** and **sample responses** for every question, go to your learnON title at www.jacplus.com.au.

Select your pathway

LEVEL 1	LEVEL 2	LEVEL 3
Questions	Questions	Questions
1, 3, 6, 12	2, 4, 9, 11	5, 7, 8, 10, 13

Remember and understand

1. State whether the following statements are true or false. Rewrite any false statement to make it true.
   a. Human female gametes are called ova and male gametes are called sperm.
   b. Mitosis is the type of cell division that is used to produce sex cells.
   c. All chromosomes are the same size.
   d. Non-homologous chromosomes have the same relative size, position of centromere and stained banding patterns.
   e. Human males possess a pair of X chromosomes (XX), whereas human females possess an X and a Y chromosome (XY).
   f. Sometimes a genetic mistake or mutation can occur that results in more or less of a particular type of chromosome.
   g. Differences between the chromosome pair size, shape and banding can be used to distinguish them from each other and to construct a karyotype.
   h. Telomeres (caps of DNA on the tip of the chromosome), which enable DNA to be replicated safely without losing valuable information, shorten each time the cell divides.

2. Match the term to its description in the following table.

Term	Description
a. Autosomes	A. A molecule that contains genetic information and is located inside the nucleus of a eukaryotic cell
b. Chromosome	B. A piece of genetic information that contains the instructions for making a particular polypeptide
c. DNA	C. Another name for body cells that are not sex cells
d. Fertilisation	D. Another name for sex cells
e. Gametes	E. The fusion of the sperm and the ovum
f. Gene	F. The location of DNA within your cells
g. Linked	G. The name given to non-sex chromosomes
h. Locus	H. Genes located on the same chromosome
i. Nucleus	I. The location of a gene on a chromosome
j. Somatic cells	J. A structure containing genes, located in the nucleus of eukaryotic cells and only visible when the cell is about to divide or is in the process of dividing

3. Are chromosomes always visible in a cell? Explain.
4. Explain how a karyotype can be identify to determine the following.
   a. The gender of an individual
   b. Chromosomal abnormalities
5. Distinguish between the following pairs of terms.
   a. Ovum and sperm
   b. X chromosome and Y chromosome
   c. Sex chromosomes and autosomes
   d. Somatic cells and sex cells
   e. Mitosis and meiosis
   f. Homologous and non-homologous
   g. Gene and DNA
6. Refer back to and carefully and observe figure 2.9 which shows some features of human chromosomes, and answer the questions.
   a. Is chromosome 6 larger or smaller than chromosome 2?
   b. Which is smaller, the X chromosome or the Y chromosome?

Apply and analyse

7. SIS Suggest why chromosomes are stained with dyes. What observations would you expect under a microscope if a dye wasn't used?
8.

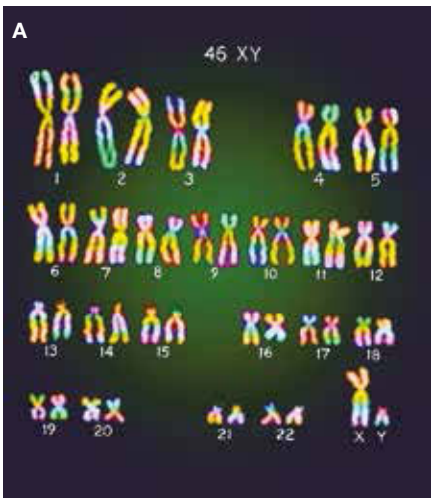

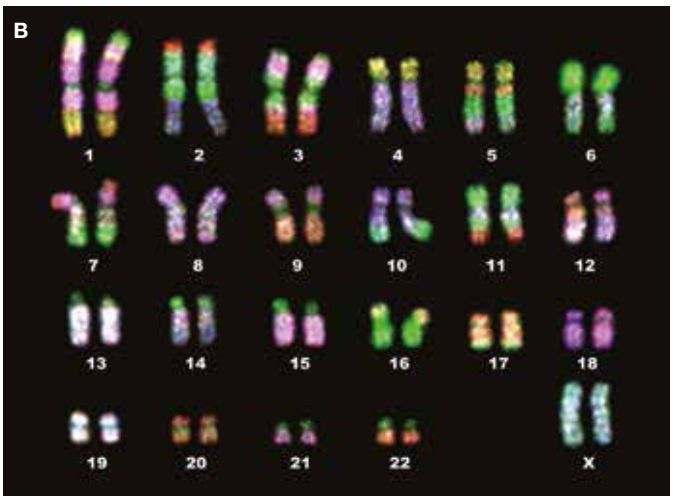

The following questions refer to figures A and B.

a. Carefully observe figures A and B and suggest features that are useful in pairing the chromosomes.
b. On the basis of information in the karyotype, suggest the gender of A and B. Justify your responses.
c. Suggest why karyotyping can be carried out only on cells that are about to divide.

9.

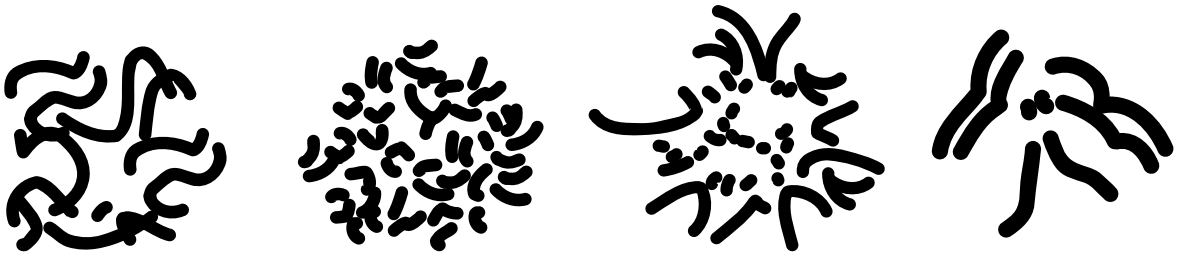

SIS Observe the figures provided that show the chromosomes belonging to four different types of organisms.

Kangaroo (6 pairs) | Human (23 pairs) | Domestic fowl (18 pairs) | Fruit fly (4 pairs)

a. Suggest whether the chromosomes are from somatic cells or sex cells. Justify your response.
b. Suggest which organisms possess chromosomes:
   i. most like humans
   ii. least like humans.
   Justify your responses.
c. Do any observations in (b) surprise you? Why?

Evaluate and create

10. SIS Each species has a particular number of chromosomes. The following table shows some examples of the number of chromosomes in the body cells of some organisms.

TABLE Number of chromosomes in body cells (non-sex cells) of some living things

Species of living thing	Number of chromosomes in each body cell	Species of living thing	Number of chromosomes in each body cell
Chimpanzee	48	Tomato	24
Euglena (unicellular)	90	Cabbage	18
Fruit fly	8	Frog	26
Human	46	Housefly	12
Koala	16	Pig	40
Onion	16	Platypus	52
Shrimp	254	Rice	24
Sugarcane	80	Sheep	54

a. Construct a column graph using the data in the table provided.
b. Identify the species with the following.
   i. Highest total number of chromosomes
   ii. Lowest total number of chromosomes
c. Carefully observe your graph, looking for any patterns. Discuss possible reasons for these.
d. Do you think that the number of chromosomes reflects the intelligence of an organism? Provide reasons for your response.
e. Suggest the number of chromosomes in the sex cells of the following.
   i. Housefly
   ii. Sheep

11.

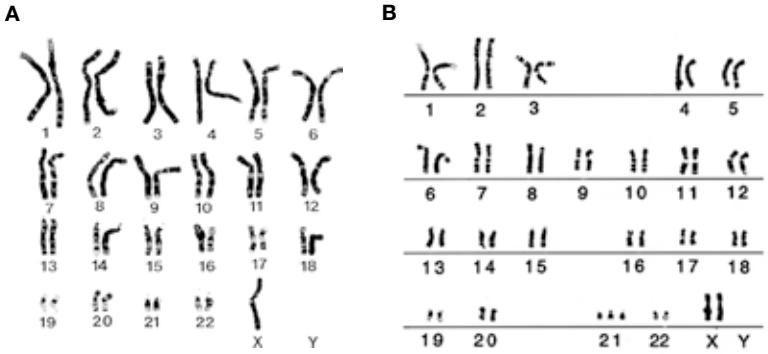

Carefully observe the karyotypes A and B.

a. Suggest the gender of the individual in A and in B. Justify your responses.
b. Use your observations and table 2.1 to suggest the following.
   i. The type of chromosome change shown in each figure
   ii. The name of the resulting genetic disorders
c. One of these disorders is also sometimes described as trisomy 21. Suggest a reason for this description.

12. If each cell nucleus has about a metre of DNA, how does it all fit in? Draw a diagram to show this.

13. SIS
a. Research and report on the following aspects of Elizabeth Blackburn's work and explain the following.
   i. Her contribution to our understanding of DNA
   ii. Her stance on stem cell science that resulted in her losing her position on the President's Council on Bioethics
b. i. What is bioethics?
   ii. What is the Presidential Commission for the Study of Bioethical Issues, and what does it have to do with science? How does it differ from the President's Council on Bioethics?
   iii. Find out more about the types of issues that have been considered by the Commission. Write four clear bullet points summarising these issues, and outline your personal opinions on them.

Fully worked solutions and sample responses are available on your digital formats.

2.3 Discovering the structure of DNA

LEARNING INTENTION

At the end of this subtopic you will be able to outline the key events in the discovery and understanding of the structure of DNA.

2.3.1 Learning about DNA

Even though DNA is as old as life itself, we have only recently been introduced to it.

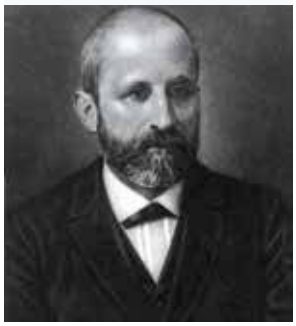

FIGURE 2.17 Friedrich Miescher

The abbreviation DNA is so well known that it is often used as a word itself. DNA is the abbreviation for deoxyribonucleic acid. As the name suggests, it is a type of nucleic acid. It was not until 1869 that people were formally introduced to DNA, when it was discovered by Friedrich Miescher. Working in a laboratory located within a castle in Germany, Miescher — a young Swiss postgraduate student — isolated DNA from the nuclei of white blood cells taken from pus on bandages. Miescher named the compound he isolated 'nuclein'.

2.3.2 The nucleotide

In 1929, over 50 years after its discovery, Phoebus Levene showed that DNA was made up of repeating units called **nucleotides**.

Each of these nucleotides consisted of

- a sugar (**deoxyribose** in DNA)
- a phosphate group
- a **nitrogenous base** (adenine (A), thymine (T), guanine (G) or cytosine (C))

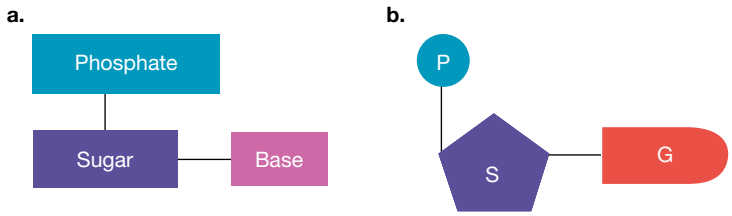

FIGURE 2.18 **a.** The structure of a nucleotide **b.** A nucleotide containing the nitrogenous base guanine

nucleotides compounds (DNA building blocks) containing a sugar part (deoxyribose or ribose), a phosphate part and a nitrogen-containing base that varies

deoxyribose the sugar in the nucleotides that make up DNA

nitrogenous base a component of nucleotides that may be one of adenine, thymine, guanine, cytosine or uracil

SCIENCE AS A HUMAN ENDEAVOUR: Discovering DNA as the carrier of genetic material

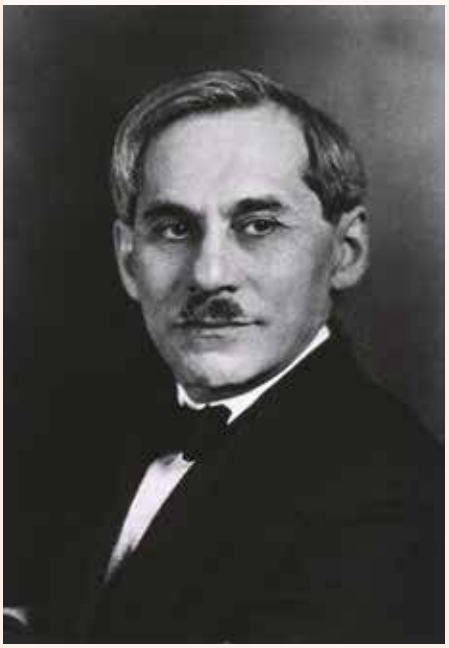

FIGURE 2.19 Phoebus Levene

Phoebus Levene (see figure 2.19) suggested that the nucleotides could be joined together to form chains. Although his theory was correct in terms of the chain formation, it was incorrect in other aspects of its structure. His tetranucleotide model, which proposed that DNA had equal amounts of all four nitrogenous bases, contributed to scientists of the time favouring proteins, rather than DNA, as the carrier of genetic information.

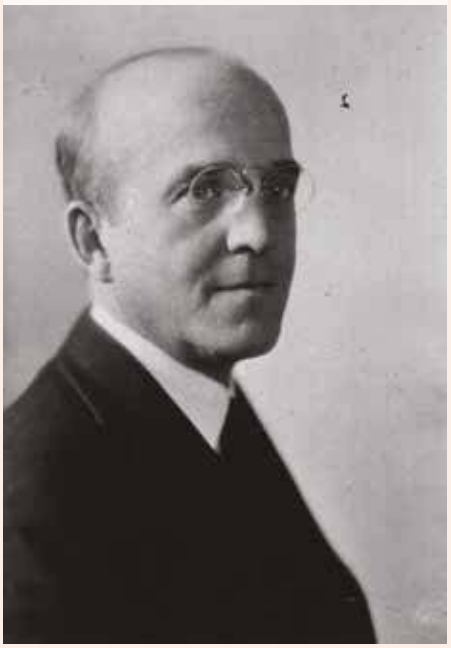

FIGURE 2.20 Oswald Avery

The experiments of Alfred Hershey and Martha Chase in 1953 supported those of Oswald Avery in 1943 (figure 2.20), suggesting that DNA was the molecule through which genetic information was carried between generations, not proteins.

2.3.3 A with T and G with C

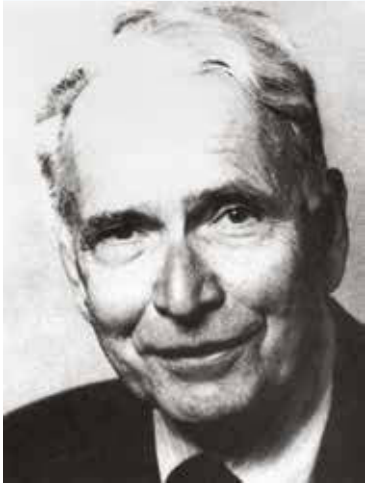

FIGURE 2.21 Erwin Chargaff

In 1950, Erwin Chargaff (see figure 2.21) contributed to our understanding of the structure of DNA by his careful and thorough analysis of the four different types of nucleotides and their ratios in DNA. His research led to the concept of base pairing.

This concept states that in DNA:

- every adenine (A) binds to a thymine (T)
- every cytosine (C) binds to a guanine (G).

This is now known as **Chargaff's rule**.

Therefore, any strand of DNA should have equal numbers of A and T, and equal numbers of C and G.

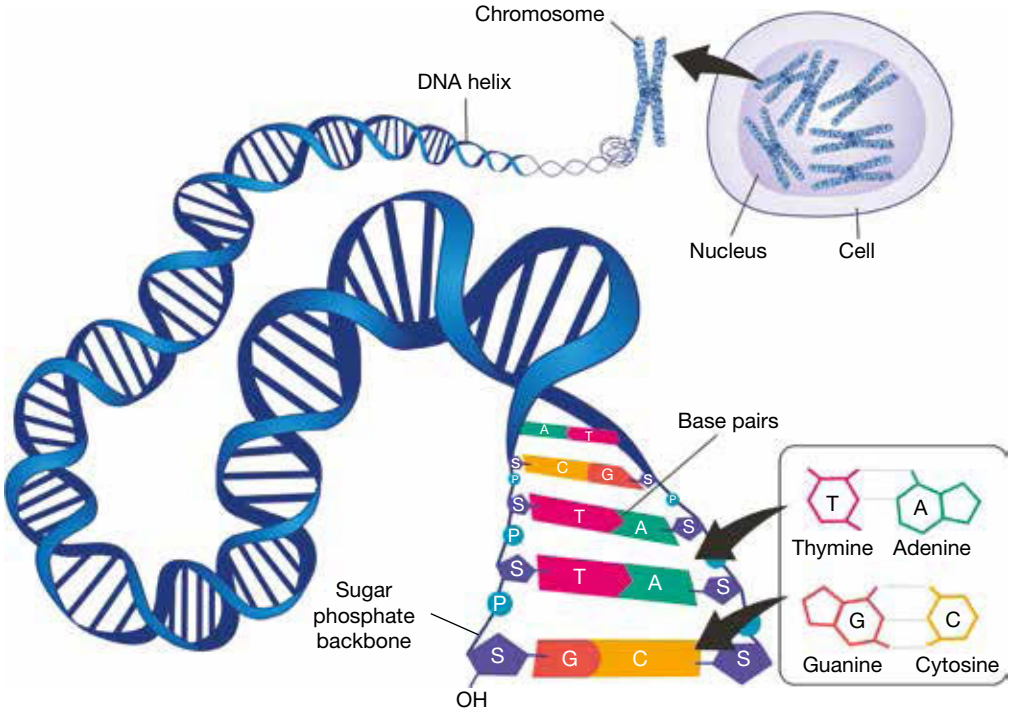

FIGURE 2.22 Observing DNA base pairing within a strand of DNA. Think of base pairing like puzzle pieces matching together.

The different bases in the double stranded DNA molecules are bonded using a special bond known as a hydrogen bond. While C and G bond together with three hydrogen bonds, T and A bond together with two hydrogen bonds. The base-pairing rule and the presence of hydrogen bonds can be seen in figure 2.22.

ewbk-5350

int-8124

2.3.4 Understanding the structure of DNA

The next piece of the puzzle of solving the structure of DNA was contributed (some say without her knowledge) by Rosalind Franklin. Rosalind Franklin and Maurice Wilkins had decided to crystallise DNA so that they could make an X-ray pattern of it (as seen in figure 2.23). They specialised in making images using the properties of X-rays of biological molecules so the images could be analysed to find out

Chargaff's rule a rule that states the pairing of adenine with thymine and cytosine with guanine

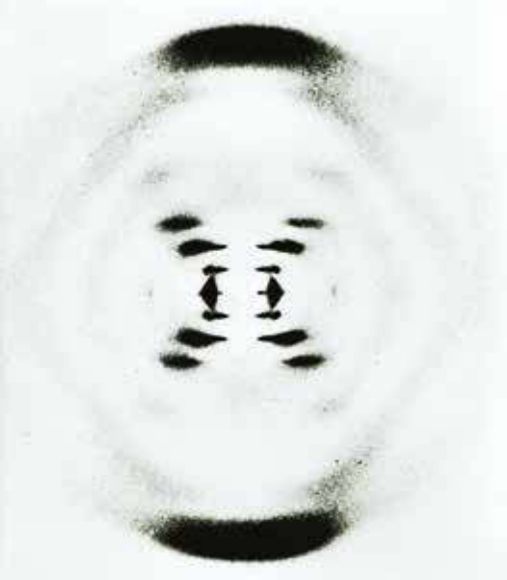

FIGURE 2.23 Rosalind Franklin's X-ray picture provided important clues about the shape of the DNA molecule.

information about their three-dimensional structures. Franklin's X-ray picture of a DNA molecule (figure 2.23) provided important clues about the shape of the molecule.

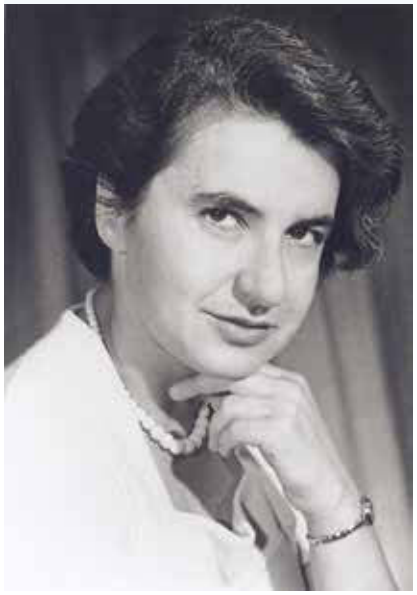

FIGURE 2.24 Rosalind Franklin provided a key clue to solve the structure of DNA.

2.3.5 Discovering the double helix

James Watson and Francis Crick were building a DNA model to try to solve its structure. They were shown Franklin's image of DNA, which strongly suggested that DNA had a helical shape. They used this information, as well as that from Chargaff and other researchers (such as their American colleague Linus Pauling), to successfully solve the structure of DNA. At last the structure was identified!

eles-4213

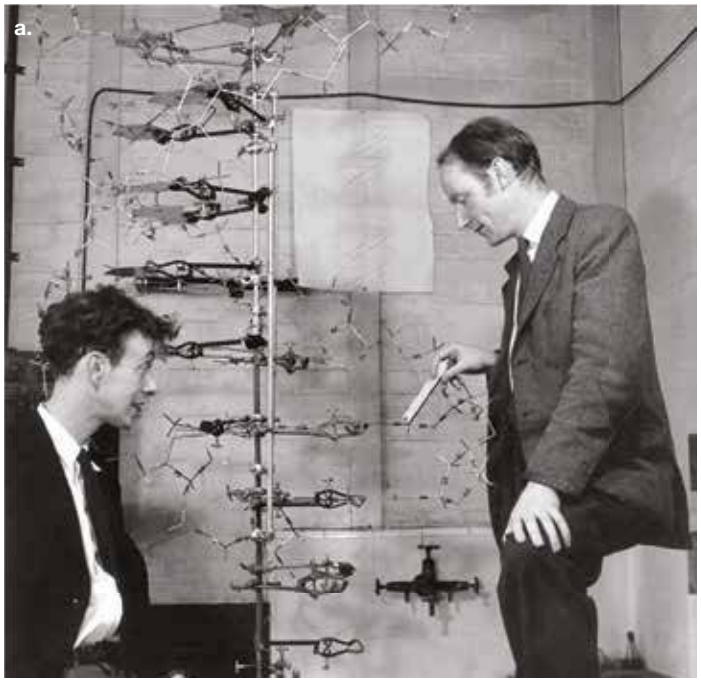

FIGURE 2.25 **a.** Watson (left) and Crick (right) with their model of part of a DNA molecule in 1953
b.

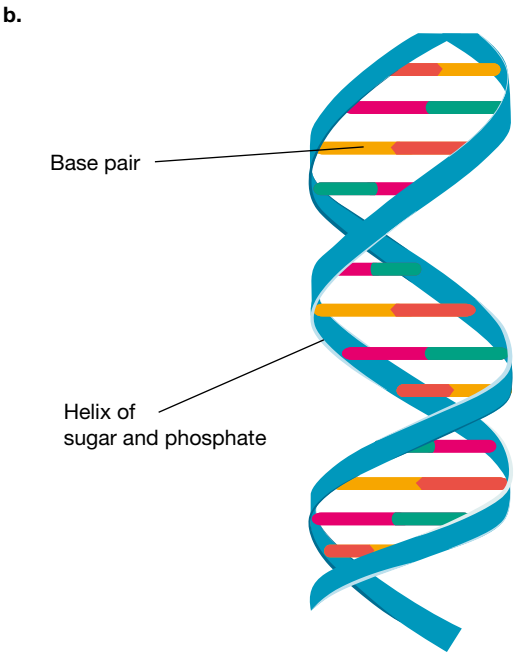

A schematic structure of a DNA double helix

DISCUSSION

Rosalind Franklin and Maurice Wilkins were critical in discovering the structure of DNA; however, most of the credit is given to Watson and Crick. If Maurice Wilkins and Rosalind Franklin had a more harmonious working relationship, do you think Franklin would have been involved in writing the scientific paper where the structure of DNA was first described, and that she would have been given the same credit for discovering the structure of DNA as Watson and Crick?

elog-0695

INVESTIGATION 2.3

Constructing a model of DNA

Aim

To construct a DNA model in order to represent the structure of DNA

Materials

Various materials to assist you to create a model – some suggestions include pipe cleaners, straws, paper, icypole sticks, paperclips, toothpicks or playdough

Method

1. In groups of two, construct a model of DNA using items you have available. In your model, you need to ensure that you:
   - clearly show the four different types of nitrogenous bases
   - have at least eight base pairs in total, ensuring you follow Chargaff's rule
   - are able to show the double helix structure of DNA.
2. Label all parts of your DNA model. You may choose to use a legend or key to assist you.

Results

Draw a clearly labelled diagram of your DNA model.

Discussion

1. Evaluate your model.
   a. Which aspects of the structure of DNA does your model show accurately?
   b. In what ways is your model different from an actual DNA molecule?
2. a. How many of each of the following nitrogenous bases were in your model?
   i. Adenine ii. Guanine iii. Cytosine iv. Thymine
   b. How did you represent each of these?
3. Bonds that connect the two strands of DNA are known as hydrogen bonds. What did you use to represent these hydrogen bonds?
4. DNA when stretched out is incredibly long. However, it can condense in such a way that the total length is very small. This can occur by wrapping it around special proteins known as histones (visualise this as being like wrapping toilet paper tightly around a toilet roll). If you had to adjust your model to show this, how would you do this ? Summarise the process you would use.

Conclusion

Summarise your investigation, outlining how your model showed the structure of DNA.

on Resources

eWorkbook	DNA (ewbk-5352)
Video eLessons	Rosalind Franklin and Watson and Crick (eles-1782) DNA structure (eles-4166)
Interactivity	Complementary DNA (int-0133)
Weblink	The history of DNA timeline
assesson	Additional automatically marked question sets

2.3 Exercise

learnON

To answer questions online and to receive **immediate feedback** and **sample responses** for every question, go to your learnON title at www.jacplus.com.au.

Select your pathway

LEVEL 1	LEVEL 2	LEVEL 3
Questions 1, 3, 6	Questions 2, 5, 8	Questions 4, 7, 9, 10

Remember and understand

1. State whether the following statements are true or false. Rewrite any false statement to make it true.
   a. DNA are the subunits of nucleotides.
   b. DNA was first isolated from the nuclei of white blood cells taken from pus on bandages.
   c. Miescher named the compound he extracted from cell nuclei 'nuclein'.
   d. Prior to DNA being proposed as the molecule that passes genetic information between generations, it was thought to be protein molecules.
   e. According to Chargraff's rule, adenine binds to guanine and cytosine binds to thymine.
   f. A nucleotide is made up of a phosphate group, a sugar, and a nitrogenous base.
   g. All nucleotides that make up DNA contain the same type of nitrogenous base.
   h. DNA has the structure of a double helix.
2. Match the scientist to their scientific contribution in the following table.

Scientist	Scientific contribution
a. Erwin Chargaff	A. The scientist who first isolated (discovered) DNA.
b. Francis Crick	B. The scientist who showed that DNA was made up of repeating units called nucletotides joined together to form chains.
c. Friedrich Miescher	C. The scientist who, together with Alfred Hershey and Oswald Avery, suggested that, rather than protein, DNA was the molecule through which genetic information was carried between generations.
d. Martha Chase	D. The scientist who, together with James Watson, suggested DNA has the structure of a double helix.
e. Phoebus Levene	E. The scientist whose research led to the concept of base pairing, which states that in DNA every adenine (A) binds to a thymine (T), and every cytosine (C) binds to a guanine (G).
f. Rosalind Franklin	F. The scientist whose X-ray diffraction picture provided important clues about the shape of the DNA molecule.

3. Use a diagram to show how the nucleotides that make up DNA are organised.
4. Outline what the research of Hershey, Chase and Avery suggested.

Apply and analyse

5. SIS Chargaff's rule was an important discovery in gaining understanding about the structure of DNA.
   a. Describe what is meant by Chargaff's rule.
   b. An examination determined that a specific fragment of DNA was 23 per cent adenine. What percentage would you expect the following to be?
      i. Thymine ii. Guanine iii. Cytosine
6. Describe the contributions of Rosalind Franklin, Maurice Wilkins, James Watson and Francis Crick to the discovery of the structure of DNA.
7. SIS Find out more about DNA and how knowledge about its structure is being used in research and other applications. Write five clear examples of this.

Evaluate and create

8. SIS Assume Watson and Crick used the scientific method to allow them to discover the structure of DNA. Write an aim and hypothesis they may have used to assist in their discovery.
9. SIS Investigate more about the history of how we have obtained our genetic knowledge. Present your findings as a timeline.
10. Investigate, provide examples and evaluate the effect that our increased knowledge about the structure and function of DNA has had on the following.
    a. Our species
    b. Other species
    c. Our planet

Fully worked solutions and sample responses are available in your digital formats.

2.4 Unlocking the DNA code

LEARNING INTENTION

At the end of this subtopic you will be able to explain how the code in DNA is transcribed into mRNA and then translated into proteins.

2.4.1 The universal genetic code

Did you know that all living things share the same genetic letters? This universal genetic language provides strong evidence that all life on Earth evolved from one ancient cell line.

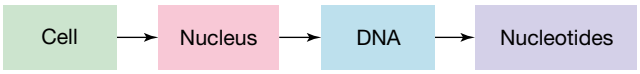

FIGURE 2.26 The hierarchical relationship between the cell, nucleus, DNA and nucleotides

All DNA is made up of nucleotides and the same four nitrogenous bases: adenine, guanine, cytosine and thymine. The order these bases appear is what makes each organism unique.

Like other eukaryotic organisms, DNA is located within the nucleus and mitochondria of your cells. These differences will be considered later. In this topic, we will focus mostly on nuclear DNA.

DNA provides the blueprint or instructions for **proteins** to be created, with different sections of DNA (genes) coding for particular proteins.

2.4.2 Stepping down the DNA ladder

Nucleotides are the **monomers** of nucleic acids. So, like other **nucleic acids**, DNA molecules are **polymers** of nucleotides.

Each nucleotide is made up of three parts: a sugar part, a phosphate part and a nitrogenous base (refer to figure 2.27).

While the sugar (in this case, deoxyribose) and phosphate are always the same for each nucleotide in DNA, the nitrogenous base may vary. The four possible bases in DNA are adenine (A), thymine (T), cytosine (C) and guanine (G).

proteins molecules, such as enzymes, haemoglobin and antibodies made up of amino acids

monomers molecules that are the building blocks of larger molecules known as polymers

nucleic acids molecules composed of building blocks called nucleotides, which are linked together in a chain

polymers molecules made of repeating subunits of monomers joined together in long chains

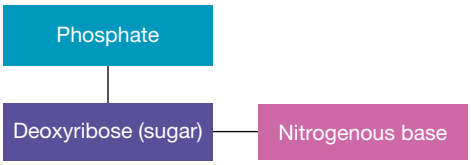

FIGURE 2.27 Reviewing the parts that make up a nucleotide

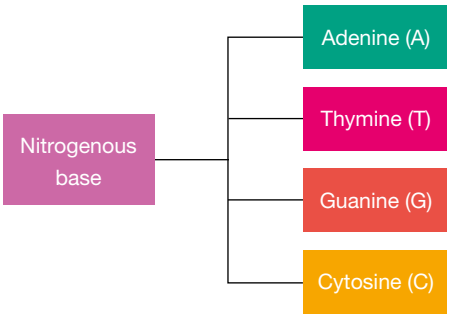

FIGURE 2.28 The different nitrogenous bases in DNA

The nucleotides are joined together in a chain. The sugar and phosphate parts make up the outside frame and the nitrogenous bases are joined to the sugar parts (refer to figure 2.29). In DNA, two strands, joined by hydrogen bonds, come together to form a double- stranded DNA molecule (refer to figure 2.30).

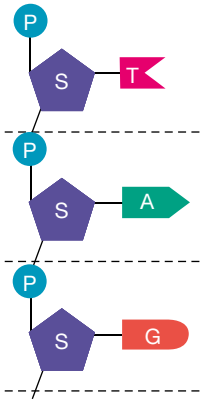

FIGURE 2.29 Nitrogenous bases are attached to the sugar part of the nucleotide.

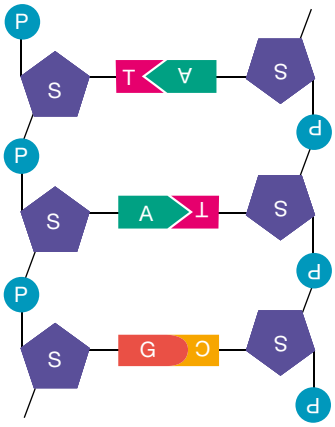

FIGURE 2.30 DNA forming a double stranded molecule

2.4.3 Nitrogenous bases in pairs

A DNA molecule is made up of two chains of nucleotides. Hydrogen bonds join them at their complementary (or matching) nitrogenous base pairs. Adenine binds to thymine and cytosine to guanine. This matching of the nitrogenous bases is often referred to as the base-pairing rule or Chargaff's rule.

For example, a segment of DNA that has one strand with the code GATTACA would have a complementary strand of CTAATGT. The bases in its double-stranded view would be as follows:

G A T T A C A

C T A A T G T

DNA molecules have the appearance of a double helix or spiral ladder. Using the spiral ladder metaphor, DNA could be considered as having a sugar–phosphate backbone or frame, and rungs or steps that are made up of **complementary base pairs** of nitrogenous bases joined together by hydrogen bonds.

complementary base pairs in DNA, specific base pairs will form between the nitrogenous bases adenine (A) and thymine (T) and between the bases cytosine (C) and guanine (G)

triplet a sequence of three nucleotides in DNA that can code for an amino acid

2.4.4 Unlocking DNA codes

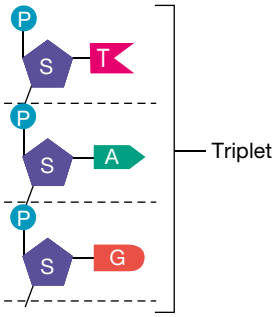

FIGURE 2.31 A triplet is made of three nucleotides.

The sequence of nucleotides in DNA is often described in terms of the nitrogenous bases that they contain. These are often read in groups of three — this group of three is known as a **triplet** (as seen in figure 2.31, with the triplet TAG).

The DNA code is read three bases at a time. Although some of these DNA triplets code for a start (for example, TAC) or stop (for example, ATT, ATC or ACT) instruction, most code for a particular **amino acid**. The triplet GAT, for example, codes for the amino acid aspartic acid. The process of making proteins will be further explored in section 2.4.6.

The sequence of these triplets in DNA contains the genetic information to assemble your body's proteins from amino acids. This includes all of your hormones, enzymes, antibodies and many other proteins that are essential for your survival. One of these triplets (or its bases) being incorrect or missing may result in a protein not being coded for or produced — which could result in death.

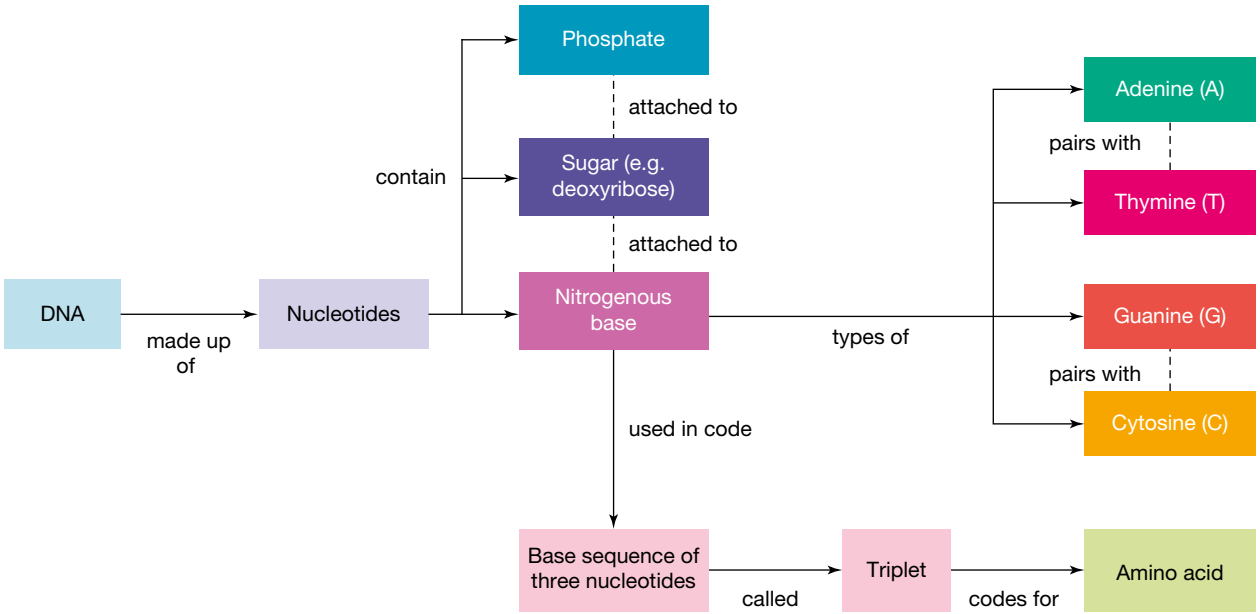

FIGURE 2.32 The links between DNA and proteins

DISCUSSION

All cells of a particular living thing, such as a spider, have the same sets of genetic instructions, but not all of that organism's cells have the same structure and function. Suggest what causes this and why cell specialisation is so important.

2.4.5 Introducing RNA

Like DNA, **ribonucleic acid (RNA)** is a type of nucleic acid and is made up of nucleotides. Its nucleotides, however, are different from those of DNA.

Unlike DNA, RNA:

- contains the sugar **ribose** (instead of deoxyribose)
- contains the nitrogenous base uracil (instead of thymine)
- is shorter and single-stranded, so it can fit through a nuclear pore.

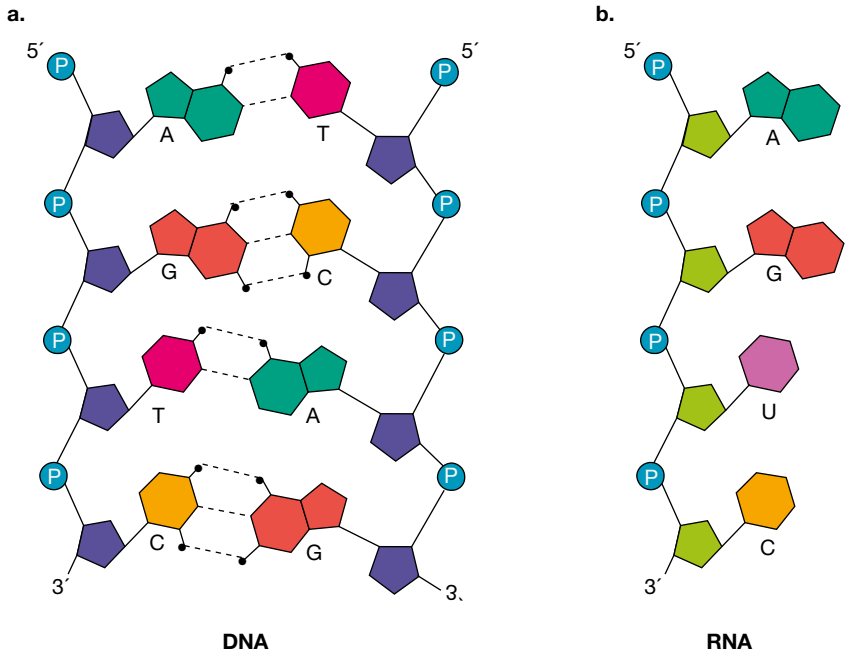

FIGURE 2.33 Comparing the differences between **a.** DNA and **b.** RNA

These differences are highlighted in figure 2.33.

amino acid an organic compound that forms the building blocks of proteins

ribonucleic acid (RNA) a type of nucleic acid that contains ribose sugar

ribose the sugar found in nucleotides of RNA

RNA comes in three mains forms: **messenger RNA (mRNA)**, **transfer RNA (tRNA)** and **ribosomal RNA (rRNA)**. All are involved the process of protein synthesis.

2.4.6 Protein synthesis: reading the code

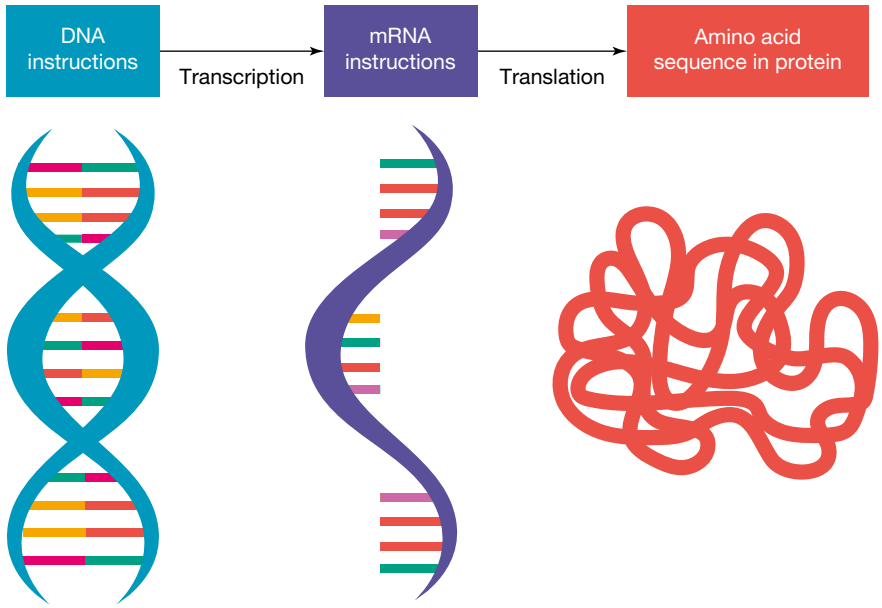

FIGURE 2.34 The process of reading DNA to produce a protein

As previously introduced, the instructions for making proteins are coded for in the sequence of nitrogenous bases in DNA. DNA, however, cannot get out of the nucleus because it is too big to fit through the nuclear pores. So, DNA makes mRNA by a process called **transcription**. The RNA then moves to a **ribosome** in the cytoplasm where the genetic message is translated into a protein in a process known as **translation**.

messenger RNA (mRNA) single-stranded RNA transcribed from a DNA template that then carries the genetic to a ribosome to be translated into a protein

transfer RNA (tRNA) molecules located in the cytosol that transport specific amino acids to complementary mRNA codons in the ribosome in the ribosome

ribosomal RNA (rRNA) a special type of RNA that forms the structure of ribosomes

transcription the process by which the genetic message in DNA is copied into a mRNA molecule

ribosome organelle found in the cells of all organisms in which translation occurs

translation the process in which amino acids are joined in a ribosome to form a protein

ACTIVITY: Metaphors and DNA

With increased knowledge and understanding, previous metaphors used to describe DNA are increasingly appearing to be inadequate in describing its complexities. The double helix, for example, describes its shape but not its function.

a. Find out more about two of the following metaphors and suggest reasons each is becoming less useful.

- Double helix
- Computer code of life
- Chemical building block
- Alphabet of life
- Blueprint
- Book of life

b. In six words or fewer, suggest a metaphor that could be used to communicate what DNA is all about — especially to those who do not have a background in biology. Provide reasons to support the use of your metaphor.

2.4.7 Transcription

The first step in making a protein involves the unzipping of the gene's DNA. When the relevant part of the DNA strand is exposed (the template strand), a special copy of the sequence is produced in the form of messenger RNA (mRNA).The process of making this complementary mRNA copy of the DNA message is called transcription.

The steps of transcription

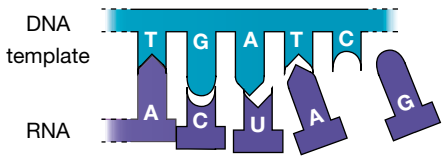

FIGURE 2.35 Using a DNA template to make an mRNA transcript

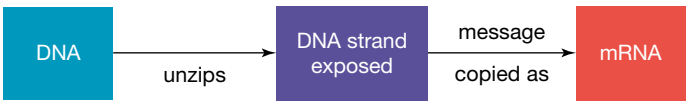

FIGURE 2.36 A section of the DNA unzips so that the mRNA copy can be made.

In the process of transcription:

1. DNA is unzipped (the two strands are separated).
2. One strand is used as a template strand.
3. RNA nucleotides that are complementary to the DNA template are added to form a mRNA strand using a special enzyme known as RNA polymerase. (The complementary mRNA codon for the start triplet TAC in DNA, for example, would be AUG.)
4. The newly synthesised mRNA is released from the template.
   For example, a DNA template with the sequence TACGACG would be transcribed into mRNA as AUGCUGC.
   Remember, there is no T in RNA — it is instead replaced with a U.

As its name suggests, messenger RNA (mRNA) passes through the pores of the nuclear membrane into the cytoplasm to take its genetic copy of the protein instruction message to ribosomes. These may be free floating in the cytosol or attached to the rough endoplasmic reticulum.

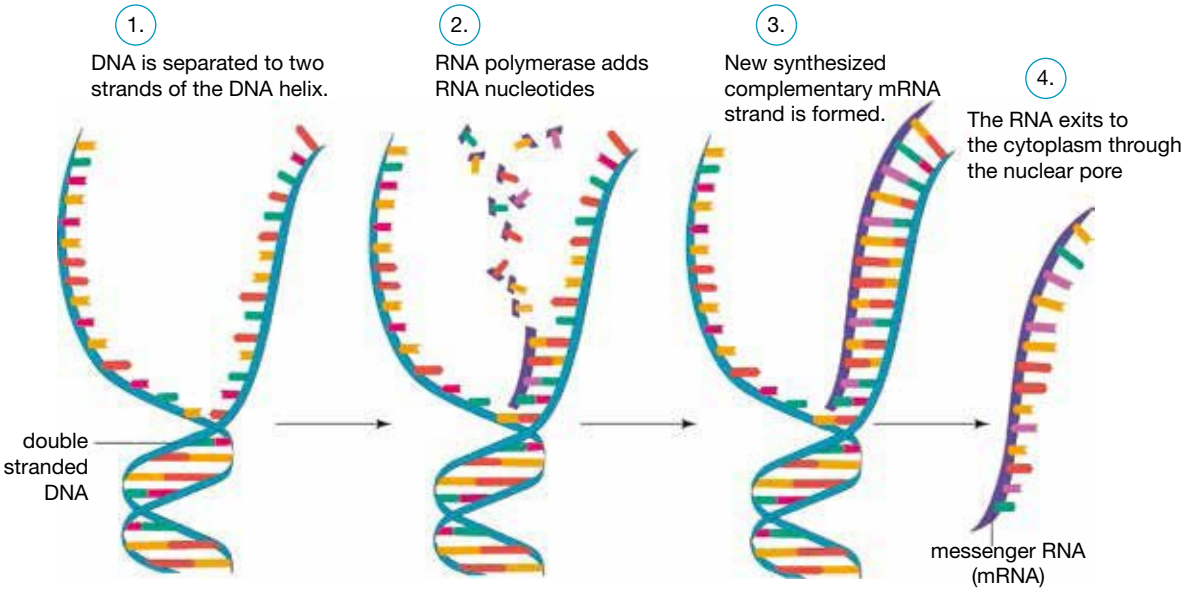

FIGURE 2.37 Summarising the process of transcription

During transcription, an RNA molecule is formed with bases complementary to the DNA's base sequence.

When transcription finishes, modifications are made to the DNA before it leaves the nucleus. A special cap and tail are added to either side of the mRNA. Sections of DNA known as introns are removed (non-coding sequences), leaving sections called exons (which have the information required to form a protein in translation).

on Resources

- **Video eLesson** Transcription (eles-4167)
- **Interactivity** Transcription (int-8125)

2.4.8 Translation

Ipsa scientia potestas est. Unless you speak Latin, you will need some help to translate this sentence! Once it is translated, you can then do something with it. This is similar to the meaning of the sentence: Knowledge itself is power.

Once the mRNA has reached the ribosome, its message needs to be translated into a protein. The mRNA is read is groups of three. This group of three is known as a **codon**. Each codon provides the instructions to add a specific amino acid, as shown in figure 2.38.

The ribosome and another type of molecule called transfer RNA (tRNA) are involved in this process. tRNA already located in the surrounding cytosol collects and transfers the appropriate amino acid to its matching code on the mRNA. These amino acids are joined together by peptide bonds to make a protein (or polypeptide), as seen in figure 2.38.

codon sequence of three bases in mRNA that codes for a particular amino acid

The steps of translation

In the process of translation:

1. mRNA enters the ribosome and is read one codon at a time (always starting with AUG).
2. A tRNA molecule brings the matching amino acid for the codon to the ribosome. The amino acid is determined by the codon chart, as seen in figure 2.38.
3. The appropriate amino acid is added to form a protein (or polypeptide).
4. The next codon is read, and another amino acid is added.
5. Amino acids continue to be added, joining together as a protein.
6. When a STOP codon is reached, translation stops and the new protein is released.

FIGURE 2.38 Amino acid codon chart. AUG is the start codon and is usually first in an mRNA sequence.

First letter	Second letter: U	Second letter: C	Second letter: A	Second letter: G	Third letter
U	UUU Phe UUC Phe UUA Leu UUG Leu	UCU Ser UCC Ser UCA Ser UCG Ser	UAU Tyr UAC Tyr UAA Stop UAG Stop	UGU Cys UGC Cys UGA Stop UGG Trp	U C A G
C	CUU Leu CUC Leu CUA Leu CUG Leu	CCU Pro CUC Pro CCA Pro CCG Pro	CAU His CAC His CAA Gln CAG Gln	CGU Arg CGC Arg CGA Arg CGG Arg	U C A G
A	AUU Ile AUC Ile AUA Ile AUG Met	ACU Thr ACC Thr ACA Thr ACG Thr	AAU Asn AAC Asn AAA Lys AAG Lys	AGU Ser AGC Ser AGA Arg AGG Arg	U C A G
G	GUU Val GUC Val GUA Val GUG Val	GCU Ala GCC Ala GCA Ala GCG Ala	GAU Asp GAC Asp GAA Glu GAG Glu	GGU Gly GGC Gly GGA Gly GGG Gly	U C A G

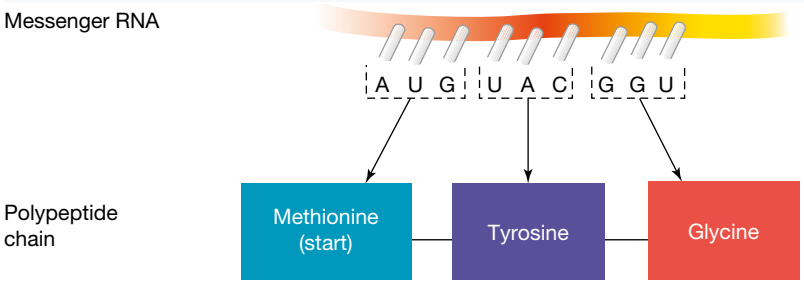

FIGURE 2.39 mRNA codons code for particular amino acids.

So, for example, if a mRNA code (shown in figure 2.39) is:

AUG – UAC – GGU

The amino acids in this protein would be (in order)

Met – Tyr – Gly

FIGURE 2.40 The process of translation

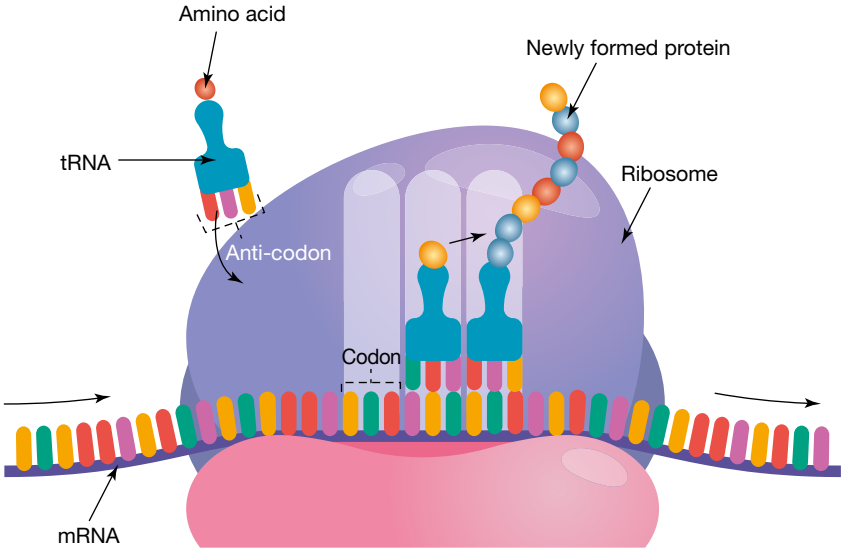

Each tRNA molecule (as shown in figure 2.40) has three bases called an anti-codon. This anti-codon is complementary to the codon on the mRNA (for example, if the codon is CAU, the anti-codon is GUA). This is what enables the tRNA to ensure the correct amino acid is being delivered.

on Resources

- **Video eLesson** Translation (eles-4168)
- **Interactivity** Translation (int-8126)

2.4.9 Precious proteins

ewbk-5354

int-8127

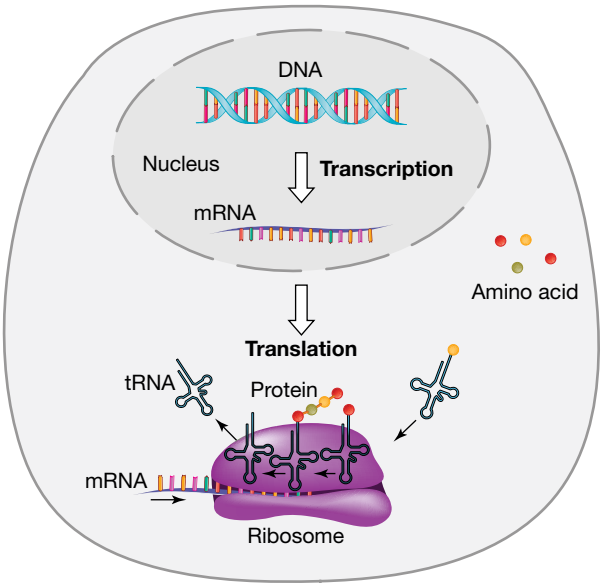

FIGURE 2.41 Summarising the process of protein synthesis

Why are proteins so important?

Proteins form parts of cells, regulate many cell activities and even help defend against disease.

- Your heart muscle tissue contains special proteins that can contract, enabling blood containing haemoglobin and hormones to be pumped through your body. Haemoglobin is a protein that carries oxygen necessary for cellular respiration.
- Many hormones are proteins. Insulin, glucagon and adrenaline, for example, are hormones that influence activities of your cells.
- Enzymes are also made up of protein and can be involved in regulating metabolic activities such as those in chemical digestion and respiration.
- Antibodies are examples of proteins that play a key role in your immune system in its defence against disease.

Plants also rely on proteins for their survival. Their growth and many other essential activities are regulated by hormones (such as auxins) and enzymes.

The production of proteins or polypeptides through transcription and translation is a carefully regulated process. The formation of proteins through this process is vital for the survival of all organisms — from single-celled bacteria to complex organisms such as humans.

ACTIVITY: Rhymes of protein synthesis

Rhymes such as the following help us remember new information. Read or sing it, spelling out the triplets and codons with your fingers. Create your own rhyme about protein synthesis.

DNA is in my genes
Tells me how to make proteins
Got my genes from Mum and Dad
Mixed them up and made me glad
DNA is in my genes
Tells me how to make proteins

DNA bases read times three
Always starting with TAC
mRNA codon would be AUG
DNA triplets tell the story of me
DNA bases read times three
Always starting with TAC

ATT, ACT, ATC
Stop making proteins for me
mRNA codons for this would be
UAA, UGA, UAG
Always in a group of three
Stop making proteins for me

2.4.10 Switched on or off?

Different genes are responsible for different characteristics, such as the colour of flower petals, the markings on a snail shell, or a person's blood group or eye colour. Every body cell in an organism has the same set of

genes, called a genome, but not all genes are active. When genes are 'active' they are able to produce a protein and when genes are 'inactive' they do not produce the protein product coded for by the gene.

Some have to be switched on to act and some have to be switched off at different stages in the life of a cell. This is why hairs do not grow on the stomach lining and cheek cells do not grow on toenails.

on Resources

eWorkbook Protein synthesis (ewbk-5356)

Video eLesson Protein synthesis (eles-4295)

assesson Additional automatically marked question sets

2.4 Exercise

learnon

To answer questions online and to receive **immediate feedback** and **sample responses** for every question, go to your learnON title at www.jacplus.com.au.

Select your pathway

LEVEL 1	LEVEL 2	LEVEL 3
Questions	Questions	Questions
1, 2, 5, 6, 12	3, 4, 7, 10, 14	8, 9, 11, 13, 15

Remember and understand

1. State whether the following statements are true or false. Rewrite any false statement to make it true.
   a. The instructions for making proteins are coded for in the sequence of nitrogenous bases in DNA.
   b. The triplet code in mRNA is referred to as an anti-codon.
   c. The process of making a complementary mRNA copy of the DNA message is called translation.
   d. mRNA passes through the pores of the nuclear membrane into the cytoplasm to take its genetic copy of the protein instruction message to ribosomes, which may be free floating in the cytosol or attached to the rough endoplasmic reticulum.
   e. tRNA transfers the appropriate amino acid to its matching code on the mRNA, and then these amino acids are joined together by peptide bonds to make a protein.
2. Identify the correct term for each of the following abbreviations:
   a. mRNA b. tRNA c. DNA
3. Match the term(s) to their description in the following table.

Term	Description
a. A, T, G, C	A. Building blocks that make up DNA
b. A, U, G, C	B. Complementary base that pairs with thymine in DNA
c. Adenine	C. Complementary base to adenine in RNA
d. Nucleotide	D. First step in protein synthesis that results in the production of mRNA
e. Ribosome	E. Four possible types of nitrogenous bases in DNA
f. Phosphate	F. Four possible types of nitrogenous bases in RNA
g. Transcription	G. Second step in protein synthesis that results in production of a protein
h. Translation	H. Site of protein synthesis
i. Triplet	I. The sequence of three nucleotides in DNA that code for a particular amino acid
j. Uracil	J. The part of a nucleotide identical in DNA and RNA

4. What is meant by the base-pairing rule? Use a diagram in your response.
5. Explain the importance of protein synthesis.

Apply and analyse

6. A section of the DNA code, showing triplet, codon and amino acids, is shown in the following table.

TABLE DNA triplets and corresponding mRNA codons and amino acids

DNA triplet	mRNA codon	Amino acid
AAT	UUA	Leucine (leu)
ACG	UGC	Cysteine (cys)
TAC	AUG	Start/methionine (met)
ATT	UAA	Stop
CGG	GCC	Alanine (ala)
CAT	GUA	Valine (val)
ATG	UAC	Tyrosine (tyr)
CCA	GGU	Glycine (gly)

A template strand of DNA is found to be:

TAC CAT CGG CCA ATG ACG CGG CGG ATT

Use the provided amino acid table to suggest the following.
   a. The corresponding mRNA strand
   b. Amino acids sequence for the protein formed
   c. The anti-codons that match each codon
7. Part of a protein was found to have the following sequence of amino acids:

met — val — ala — gln — lys — trp

Identify four possible mRNA sequences that could lead to the production of this protein.
8. SIS A section of the same gene in three separate species is shown. (*Note:* these are from the template strands used in transcription.)

Human:	AAA	GCG	GCA
Chimpanzee:	AAG	GCC	GCT
Gorilla:	AAA	ACG	TCA

   a. How many differences appear in the DNA sequence between both the chimpanzee and gorilla from humans?
   b. Transcribe and translate each of these DNA strands.
   c. How many differences appear in the amino acid sequence between both the chimpanzee and gorilla from humans?
   d. Is this the same as your findings in part (a)?
9. All cells of a particular living thing, such as a spider, have the same sets of genetic instructions, but not all of that organism's cells have the same structure and function. Suggest what causes this and why cell specialisation is so important. Discuss your response.
10. Create a table showing the differences between transcription and translation. Ensure you show the location, inputs and outputs of each process.

Evaluate and create

11. SIS Scientists have discovered a gene switch that has restored youthful vigour to ageing, failing brains in rats. Results from investigations suggest an 'on switch' for genes involved in learning. Injection of an enzyme flips the switch on and improves the learning and memory performance of older rats. Find out more about this type of research or other research that involves switching on genes. Discuss your findings.
12. Construct a Venn diagram or matrix table to summarise the similarities and differences between the following.
    a. DNA and RNA
    b. Codons and triplets
13. Construct flowcharts, diagrams or concept maps to show connections or links between the following terms.
    a. Nitrogenous base, sugar, phosphate, deoxyribose, ribose, DNA, RNA, uracil, thymine, guanine, cytosine, adenine
    b. DNA, mRNA, transcription, translation, amino acids, protein
14. SIS One of the longest genes to transcribe is the DMD gene, which codes for a protein known as dystrophin. The gene itself makes up around 0.08 per cent of the human genome. Data for this gene is shown in the provided table.

TABLE Data on the DMD gene in humans

Gene	2.3 million bases (2.3 megabases)
Primary transcript	2.1 million bases (2.1 megabases)
Mature transcript	14 000 bases
Protein	3685 amino acids

    a. Why is the length of the primary transcript smaller than the length of the gene?
    b. Why is the length of the mature mRNA transcript shorter than the primary mRNA transcript? Draw a clearly labelled diagram to show this.
    c. The gene for dystrophin takes around 16 hours to be transcribed. If this same rate of transcription was used to transcribe the CFTR gene (which is approximately 190 000 bases long), what length of time would this be expected to take?
15. SIS Muscular dystrophy is a disease in which the DMD gene contains a mutation, affecting the production of the dystrophin protein. The two forms of this disease are Duchenne (DMD) and Becker (BMD). Examples of the different causes of these muscular dystrophies are shown in the table provided.

TABLE The number of exons and amino acids in different genes

	Number of exons in mature mRNA	Amino acids in dystophin protein
Normal	79	3685
DMD	79	940
BMD	70	3200

    a. Draw a column graph showing the number of exons and the amino acids for each scenario.
    b. DMD is more severe than BMD, with individuals wheelchair bound much earlier. Those with DMD also have a much lower life expectancy. Using the results shown and your knowledge of the genetic code, suggest a reason this might be the case.

Fully worked solutions and sample responses are available on your digital formats.

2.5 Changing the code through mutations

LEARNING INTENTION

At the end of this subtopic you will be able to describe the relationship between DNA, chromosomes and mutations, and outline the factors that contribute to causing mutations.

2.5.1 What are mutations?

Errors or changes in DNA, genes or chromosomes can have a variety of consequences. These genetic mistakes are called **mutations**.

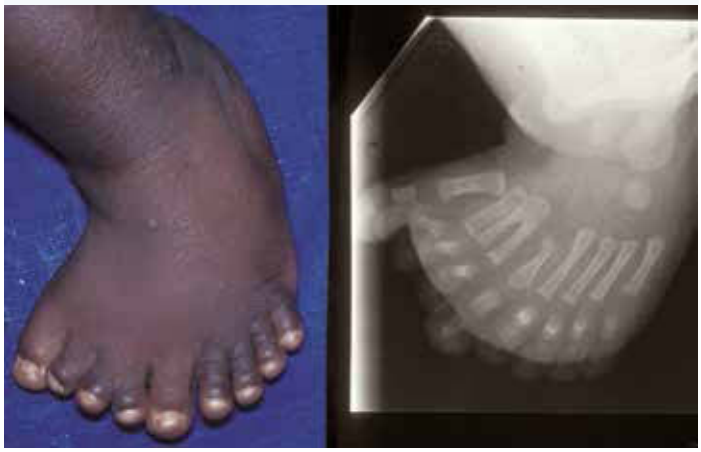

FIGURE 2.42 Polydactly is often caused by a DNA mutation

Polydactyly (meaning many digits and related to having more than ten fingers and toes) is usually due to a DNA mutation.

on Resources

Video eLesson Polydactyl cat (eles-2698)

2.5.2 DNA replication

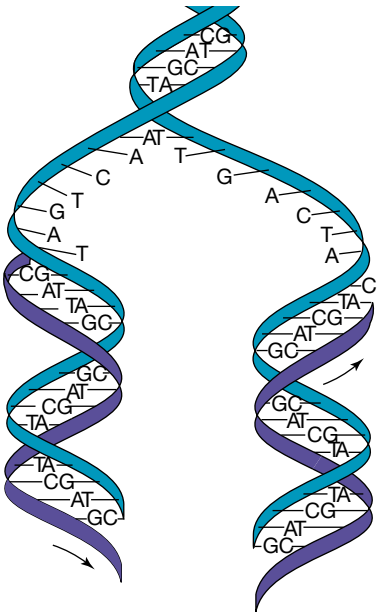

FIGURE 2.43 DNA replication is semi-conservative — a combination of original (blue) and new (purple) strands.

DNA is very stable and can be replicated into exact copies of itself. This process is called **DNA replication** and enables genetic material to be passed on unchanged from one generation to the next. DNA replication begins with the 'unzipping' of the paired strands. A new complementary strand is made for each original DNA strand. This results in the formation of two new double-stranded DNA molecules, each containing one new DNA strand and one original DNA strand. This process is vital in cell division, occurring during interphase both at the start of mitosis and meiosis.

Arrows denote direction of synthesis.

The process of DNA replication has a number of checkpoints to test for any mistakes that may be made, so that they can be corrected or destroyed. Sometimes, however, the mistakes get through this screening process. When this happens, we say that a mutation has occurred.

2.5.3 Mutagenic agents

Mutations can happen by chance or have a particular cause.

- When the cause of the mutation cannot be identified it is called a **spontaneous mutation**.
- When the cause can be identified it is referred to as an **induced mutation**.

A factor that triggers mutations in cells is called a **mutagen** or mutagenic agent.

mutations changes to DNA sequence, at the gene or chromosomal level

DNA replication process that results in DNA making a precise copy of itself

spontaneous mutation a mutation of DNA that cannot be explained or identified

induced mutation a mutation of DNA in which the cause can be identified

mutagen agent or factor that can induce or increase the rate of mutations

Examples of mutagenic agents include:

- radiation, such as ultraviolet radiation, nuclear radiation and X-rays
- chemical substances, such as formalin, asbestos, tobacco and benzene (which used to be common in pesticides)
- infectious agents, such as human papillomavirus (HPV).

As a result of the thinning of the ozone layer in the atmosphere, we are exposed to increasing amounts of UVB radiation that can damage (or mutate) our DNA. This can lead to the development of skin cancers. Protective clothing and sunscreens can help reduce our exposure to this dangerous, potentially mutagenic environmental radiation.

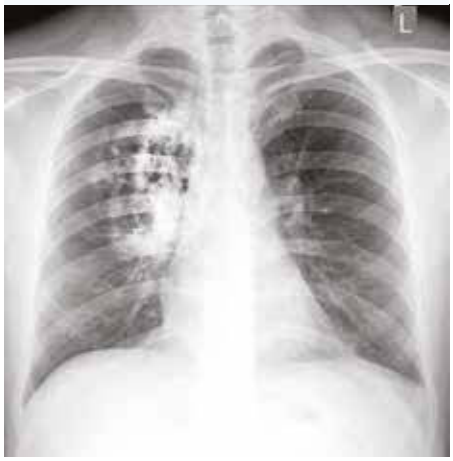

FIGURE 2.44 Mutations may result in cancerous growths (tumours) within your body, shown as foggy areas here.

on Resources

Video eLesson DNA and Hiroshima (eles-1781)

2.5.4 Errors in the code

Changes in the genetic code due to mutations may result in a particular protein not being made or a faulty version being produced.

In some cases, the production of an essential enzyme may be impaired, disrupting chemical reactions and resulting in the deficiencies or accumulation of other substances. This may cause the death of the cell and, eventually, the organism.

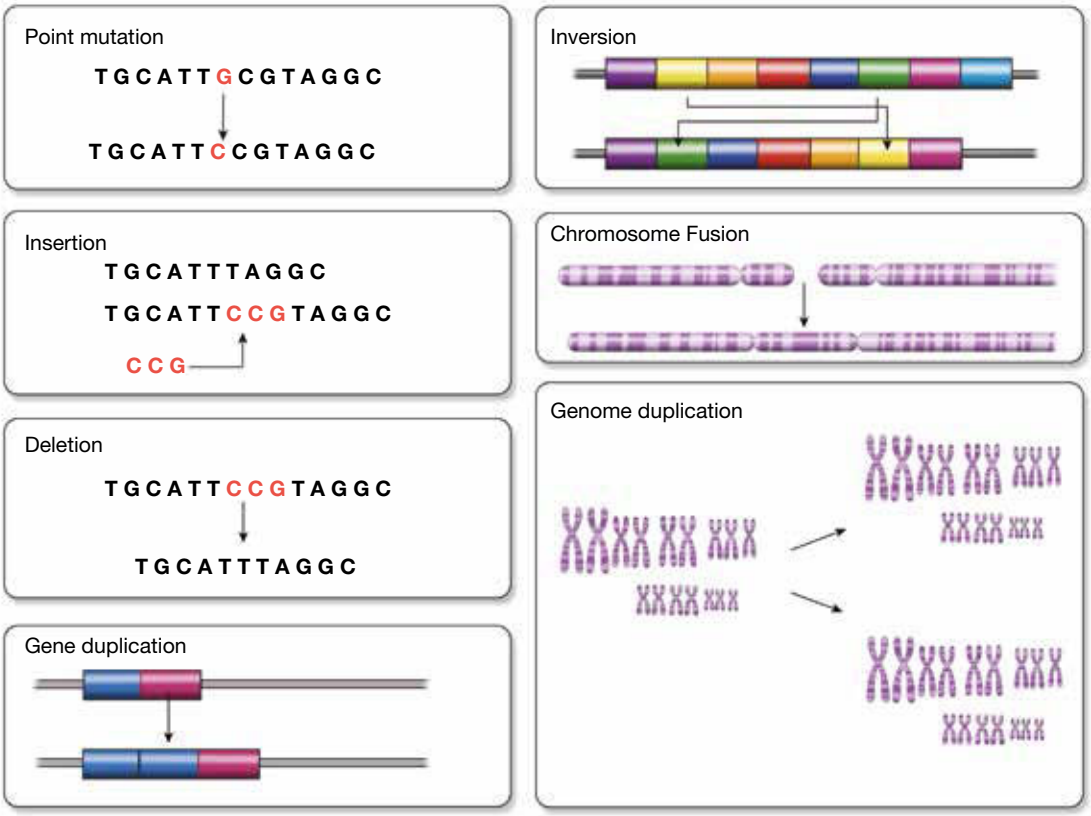

FIGURE 2.45 Different types of mutations

Point mutations

Occasionally, errors can occur during DNA replication as DNA is being copied. This means that the instructions carried by the code are not followed exactly.

This may be the result of:

- an incorrect pairing of bases
- the substitution of a different nucleotide
- the deletion or insertion of a nucleotide.

The mutation, where a single nucleotide is affected, is known as a **point mutation**. Such a point mutation can change the genetic message by coding for a different amino acid, leading to the production of a different or non-functional protein through the process of protein synthesis (as explored in subtopic 2.4). The deletion or insertion mutations are often more serious because they can cause a frameshift, altering the groups of three in which the sequence is usually read. This can have severe consequences for not just the phenotype of the organism, but also its survival.

Just like changing letters in a word can change its meaning (as seen in table 2.2), changes in the DNA sequence can change the meaning of the genetic code.

TABLE 2.2 Analogy of how mutations lead to a change in meaning from an initial message. The initial message of 'post' is changed with the insertion, deletion, inversion or substitution of letters (shown in bold).

Original	Insertion	Deletion	Inversion	Substitution
post 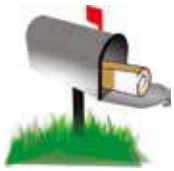	post**er** 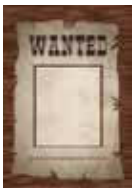	pot 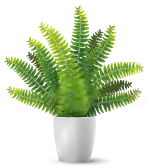	pot**s** 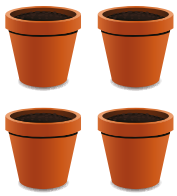	p**e**st 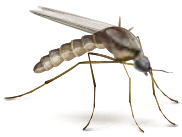

Types of point mutations

Substitution mutations

One of the most common point mutations is that of a substitution mutation, in which one base is replaced with another.

Substitution mutations can be one of three types:

- Missense mutations: where one amino acid is swapped for another (as seen in sickle-cell anaemia, outlined in the case study).
- Silent mutations: no change occurs in the amino acid.
- Nonsense: where an amino acid is changed to a STOP codon (causing a shortened protein).

point mutation a mutation at one particular point in the DNA sequence, such as a substitution or single base deletion or insertion

CASE STUDY: Sickle-cell anaemia

Sickle-cell anaemia is a disease that is usually associated with a mutation in the gene that codes for one of the polypeptides that make up haemoglobin in red blood cells. In this mutation, an adenine base is substituted by a thymine base. The result is a phenotype of misshapen red blood cells that can clump together and block blood vessels.

TABLE 2.3 Exploring mutations in sickle-cell anaemia

	Normal red blood cell	Sickle-cell red blood cell
Coding DNA sequence (complementary)	CTG ACT CCT G**A**G	CTG ACT CCT G**T**G
Template DNA sequence	GAC TGA GGA C**T**C	GAC TGA GGA C**A**C
Complementary RNA sequence	CUG ACU CCU G**A**G	CUG ACU CCU G**U**G
Amino acid sequence	leu — thr — pro — **glu**	leu — thr — pro — **val**
Phenotype of red blood cell	Normal doughnut-shaped blood cell 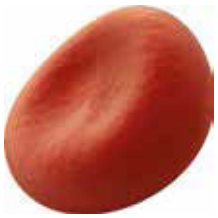	Sickle-shaped blood cell 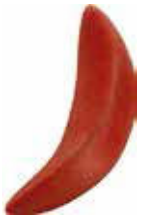

Frameshift mutations

Another type of mutation that may result from additions or deletions is a frameshift mutation. In this case, every amino acid from that point is altered, leading to a completely different amino acid code.

Imagine the following sentence:

THE FAT CAT SAT

The insertion of one 'letter' completely changes the groups of three letters, so the sentence now reads:

TH**T** EFA TCA TSA T

These mutations change the amino acid sequence drastically, because they alter all the codons after the mutation. Examples of these mutations can be seen in table 2.4.

TABLE 2.4 Examples of frameshift mutations

	Normal	Insertion	Deletion
Coding DNA sequence (complementary)	CTG ACT CCT	CT**A** GAC TCC T	CGA CTC CT
Template DNA sequence	GAC TGA GGA	GAT CTG AGG A	GCT GAG GA
Complementary RNA sequence	CUG ACU CCU	CUA GAC UCC U	CGA CUC CU
Amino acid sequence	leu — thr — pro	leu — asp— ser	arg — leu

Chromosomal mutations

Point mutations relate to changes in the DNA sequence in genes; however, mutations can also involve chromosomes. These changes may involve the addition or deletion of entire chromosomes, or the deletion, addition or mixing of genetic information from segments of chromosomes. Some examples of disorders that result from chromosome mutations are shown in table 2.5.

TABLE 2.5 Examples of human chromosome abnormalities (mutations). The risk of these mutations increases with maternal age.

Chromosome abnormality	Resulting disorder	Incidence (per live births)
Extra chromosome number 21	Down syndrome	1 in 700
Missing sex chromosome (XO)	Turner syndrome	1 in 5000
Extra sex chromosome (XXY)	Klinefelter syndrome	1 in 1000

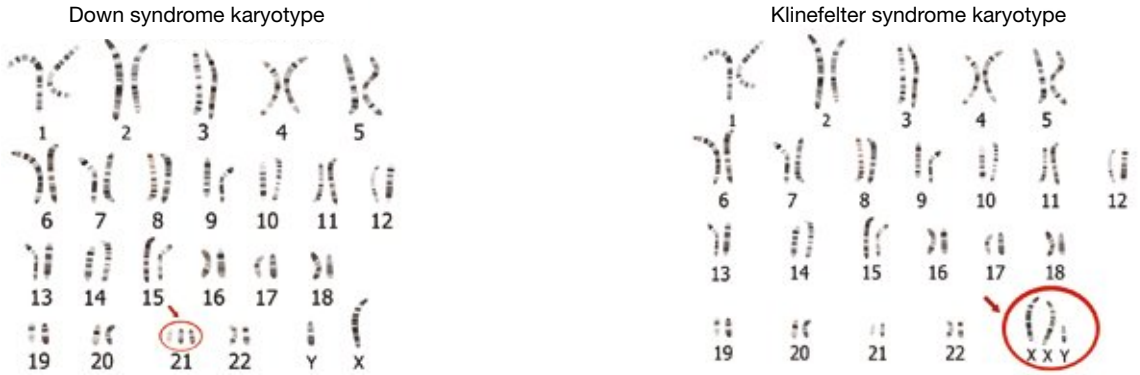

FIGURE 2.46 Two examples of karyotypes with chromosomal abnormalities

2.5.5 Mutants unite!

Not all mutations are harmful. Some mutations can increase the survival chances of individuals within a population, and hence the survival of their species. Other mutations (such as that seen in figure 2.47) are neither harmful or beneficial to individuals who possess them.

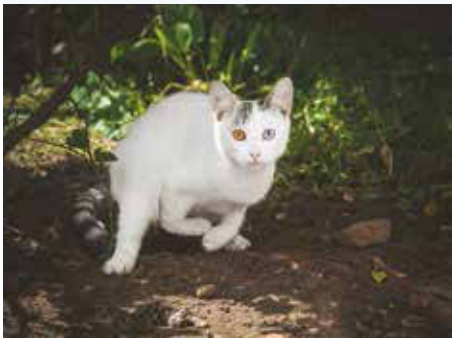

FIGURE 2.47 Heterochromaia (different eye colours) often occurs in somatic cells and is not inherited.

Spray resistance

Pesticides kill the majority of insects sprayed. Some insects within the population, however, may survive because they possess slight variations or mutations in their genes that give them resistance to the pesticide. The mutated gene in the surviving insects is passed on to their offspring, who gain that resistance too. While the insects without the resistance die out, those with resistance increase in numbers.

Good for you, but not for me

When we look at natural selection as a mechanism for evolution in topic 3, we see how mutations can be a very important source of new genetic material. While such mutations can be beneficial for the survival of the species under threat, they are not necessarily beneficial to humans. The resistance of bacteria to antibiotics, for example, has resulted in selection for antibiotic-resistant bacteria. This means we are unable to use these antibiotics to treat diseases caused by these resistant bacteria, because the drugs are no longer effective.

Malaria and sickle-cell mutation

Malaria is a disease that is very common in many parts of Africa, Asia and South America. It is caused by a parasite that is transmitted by a species of mosquito. When the mosquito bites an individual, the parasite then grows in red blood cells of its human host. This disease is one of the main global causes of human disease-related deaths.

The mutation that results in sickle-cell anaemia can increase your resistance to malaria. If you are a carrier for this trait, the parasite cannot grow as effectively in your red blood cells, which means you are less likely to die from malaria than people in the population without the allele.

2.5.6 Not all mutations are inherited

Only mutations that have occurred in the germline cells such as the sex cells or gametes (sperm and ova) are inherited. In sexually reproducing organisms, mutations that occur in somatic cells are not passed on to the next generation.

on Resources

eWorkbook	Mutations (ewbk-5358)
Video eLesson	Types of mutations (eles-4214)
Weblink	Scientists warn against vitamins
assesson	Additional automatically marked question sets

2.5 Exercise

learnon

To answer questions online and to receive **immediate feedback** and **sample responses** for every question, go to your learnON title at www.jacplus.com.au.

Select your pathway

LEVEL 1	LEVEL 2	LEVEL 3
Questions	Questions	Questions
1, 2, 6, 7	3, 4, 8, 10, 13	5, 9, 11, 12, 14

Remember and understand

1. State whether the following statements are true or false. Rewrite any false statements to make them true.
   a. Mutations in both germline and somatic cells are passed on to the next generation.
   b. Errors or changes in DNA, genes or chromosomes are called mutations.
   c. Radiation (for example, ultraviolet radiation, nuclear radiation and X-rays) is not considered to be a mutagenic agent.
   d. Changes in the genetic code due to mutations may result in a particular protein not being made or a faulty version being produced.
   e. If you are a carrier for sickle-cell anaemia, the malaria parasite cannot grow as effectively in your red blood cells, which means you are less likely to die from malaria than people in the population without the allele.
   f. All mutations are harmful.
2. a. Name the process by which DNA makes copies of itself.
   b. Explain why the model used to describe the process identified in (a) is called semi-conservative. Include a diagram in your response.
   c. Explain why it is important for DNA replication to produce exact copies of the original DNA.
3. a. Describe what is meant by the term *mutagenic agent*. Provide an example.
   b. Distinguish between the terms *spontaneous mutation* and *induced mutation*.
   c. Identify two disorders associated with chromosome mutations.
   d. Describe two examples of mutations that can increase chances of survival.
4. Outline the relationship between sickle-cell anaemia and mutated DNA.

Apply and analyse

5. a. Explain the difference between a missense, nonsense and silent mutation.
   b. An initial DNA template strand is as follows: AAA GCG TAC.
   If the second adenine (A) is changed to a guanine (G), what type of mutation has occurred (refer back to the genetic code on figure 2.38).
   c. How does this type of mutation differ from a frameshift mutation? Which would be more likely have significant effects?
6. Are mutations always detrimental? Provide an example to justify your response.
7. SIS Suggest why radiographers wear special protective clothing and use remote controls for taking X-rays.
8.

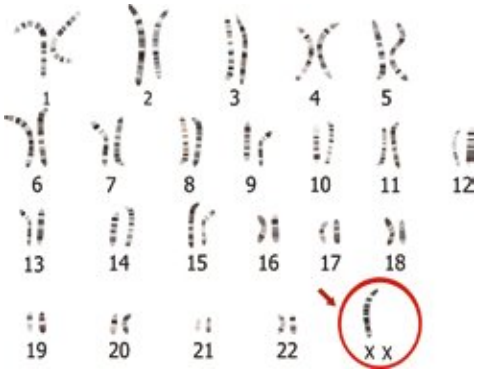

SIS The karyotype shows an individual with Turner syndrome.

Turner syndrome karyotype

   a. Describe how this karyotype differs from that of a normal human karyotype.
   b. Suggest how this mutation may have resulted.
9. The karyotype in figure 2.46 shows an individual with Down syndrome.
   a. Describe how this karyotype differs from that of a normal human karyotype.
   b. Suggest how this mutation may have resulted.
   Search online for Down syndrome research. Use your own knowledge and information found to answer the following questions.
   c. Suggest why the DSCR1 gene is of importance.
   d. On which chromosome is the DSCR1 gene located?
   e. Outline the advantage suggested by the research of possessing an extra copy of the DSCR1 gene.
10. SIS Research and report on one of the following topics.
   - Antibiotic resistance and bacteria
   - Pesticide resistance and insects
   - Sickle cell anaemia, malaria and heterozygote advantage
   - Antioxidant vitamins, brightly coloured vegetables and mutations
   - Breast cancer and the BRCA gene

Evaluate and create

11. Over the years, considerable debate has occurred over the use of taking vitamin supplements. James Watson, one of the scientists who proposed the double helical structure of DNA, is of the opinion that taking high doses of some vitamins can interfere with cancer treatment.
   a. Access the **Scientists warn against vitamins** weblink and read the article.
   b. Summarise the key points.
   c. Use the internet to find evidence for or against James Watson's claims.
   d. Outline and justify your own opinion.
12. SIS Some people claim that eating brightly coloured fruits and vegetables that are high in antioxidants can reduce the occurrence of mutations within your body.
   a. Research this claim and summarise your findings.
   b. Formulate a relevant hypothesis that could be investigated scientifically, including identification of independent, dependent and controlled variables.
   c. To enable collection of reliable data to test your hypothesis, design an investigation that also addesses any safety or ethical issues.
   d. Describe results from your investigation that would support your hypothesis.

13.

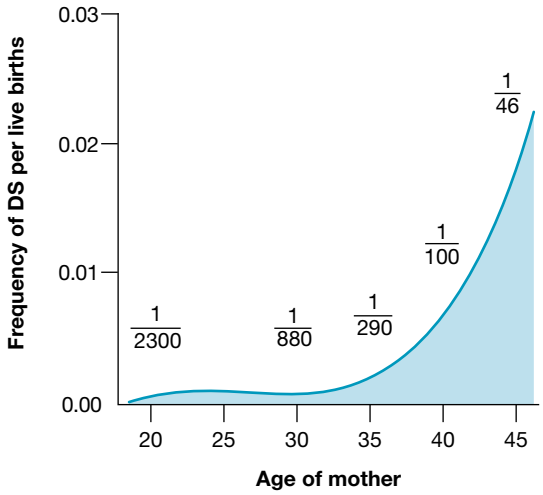

SIS The following graph shows the frequency of children being born with Down syndrome based on maternal age.
Carefully examine the graph. DS is abbreviated for Down syndrome.
   a. State the axis label of the
      i. *x*-axis
      ii. *y*-axis.
   b. Suggest how you could improve the axis labels.
   c. Suggest a title for the graph.
   d. What do you think the fractions in the graph represent?
   e. Formulate a hypothesis that would be relevant to the graph.
   f. Describe the pattern or trend.
   g. Suggest an interpretation of the data.

14. SIS Carefully examine the provided graph on the rate of sex-linked mutations in differing levels of radiation.
   a. State the axis label (including the units) of the
      i.

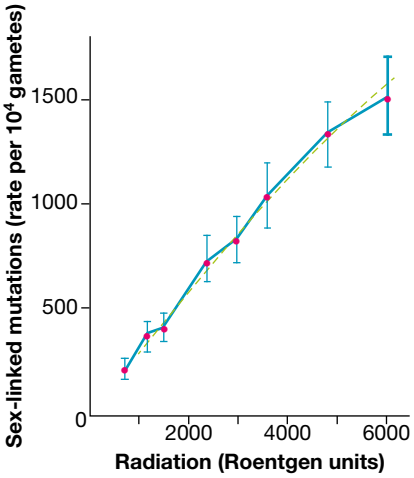

x-axis
      ii. *y*-axis.
   b. In the graph, identify the
      i. independent variable
      ii. dependent variable.
   c. Suggest a title for the graph.
   d. Explain what is meant by a sex-linked mutation.
   e. Use the graph to estimate the rate of sex-linked mutations at 2000 Roentgen units of radiation.
   f. Suggest a reason for the use of error bars on the graph.
   g. Formulate a hypothesis that would be relevant to the graph.
   h. Describe the pattern or trend. Incorporate the axis labels in your description.
   i. Suggest an interpretation of the data.
   j. Propose a question that could be used to focus further relevant research.

The rate of sex-linked mutations in differing levels of radiation

Fully worked solutions and sample problems are available in your digital formats.

2.6 Exploring patterns in the genome and genetic sequences

LEARNING INTENTION

At the end of this subtopic you will be able provide examples of how advances in technology have enabled us to sequence the human genome and explore patterns in our genetic sequences.

2.6.1 Who do you think you are?

You are incredibly special. Much of who and what you are is determined by genes. Genes determine many of the traits and characteristics that make you, you.

As a result of rapid advances in technology, the time and cost of the sequencing of your genes has dramatically reduced. As a consequence, huge amounts of genetic information is being generated.

Will you be one of the new generation of scientists who combine genetics and **bioinformatics** to make sense of how variations in our genetic sequences can affect not just what we look like, but also our health?

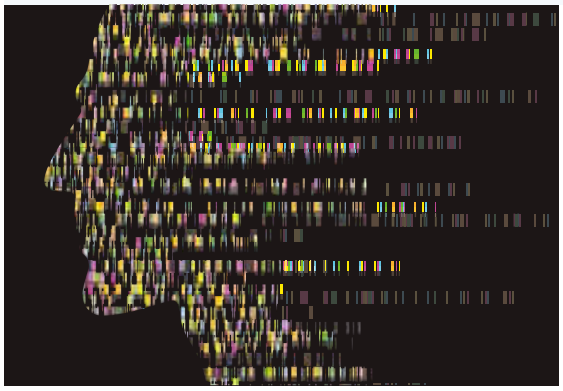

FIGURE 2.48 Your genome is what makes you unique.

2.6.2 DNA sequencing

Determining the sequence of nucleotides along a section of DNA used to be a long and tedious process. With the development of automated DNA sequencers, however, it is now faster and less costly. The process involves the addition of nucleotides that have been tagged with fluorescent dyes. A different coloured dye is used to tag each type of nucleotide (containing A, T, C or G). Some of the tagged nucleotides will attach to the DNA sample fragments. Light signals from these tagged nucleotides are detected. Computers then analyse this data and construct the DNA sequence of the sample.

The automation and use of computer analysis in DNA sequencing is an example of bioinformatics, because it involves the use of computer technology to manage and analyse biological data. The technology related to DNA sequencing is still developing and soon (if not already), millions of sequences may be able to be determined at the same time. What new scientific discoveries will result?

Similar to DNA sequencing, the genes themselves can be sequenced. Gene sequencing identifies the order of nucleotides along a gene.

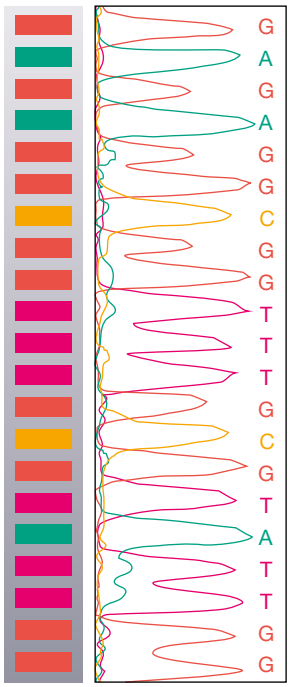

FIGURE 2.49 DNA sequencers identify the base sequence of sections of a DNA fragment.

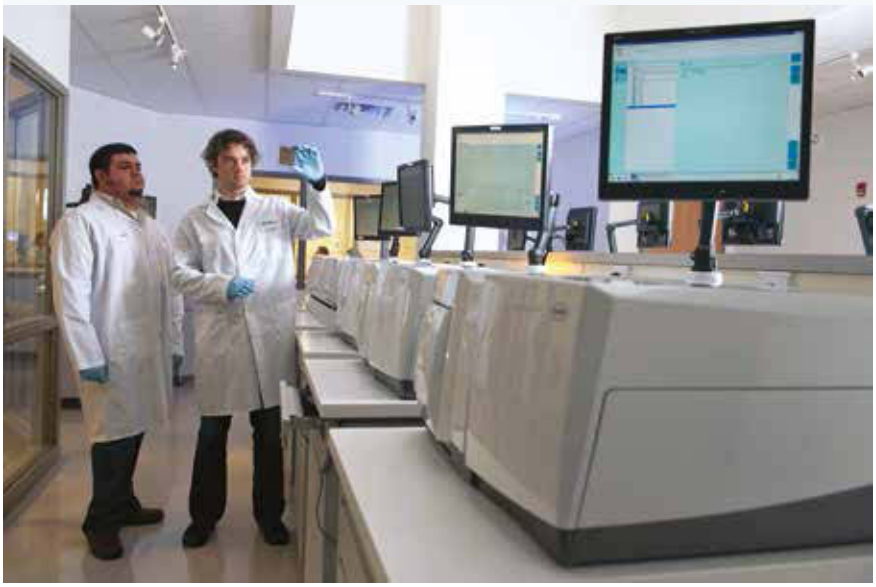

FIGURE 2.50 A DNA sequencing machine. These machines are capable of processing huge numbers of DNA sequences. One machine can sequence 400 to 600 million bases over a 10-hour run.

bioinformatics the science of analysing biological data through computers, particularly around genomics and molecular genetics

2.6.3 What is a genome?

A **genome** is the complete complement of genetic material in a cell or organism. Although there may be small variations within the members of a species, each species has a unique genome. The study of genomes is called **genomics**.

The genome size is often described in terms of the total number of base pairs (or bp). Due to the size of genomes, sometimes the genome size is described in mega base (Mb) pairs, with one mega base pair equal to a million base pairs.

genome the complete set of genes present in a cell or organism

genomics the study of genomes

2.6.4 The Human Genome Project (HGP)

Completed in 2003, the Human Genome Project (HGP) was an international investigation to identify, sequence and study the genetic instructions within humans. The key findings from the HGP were that the human genome has a size of around three billion base pairs (or 3000 Mb) and contains around 20 000 to 25 000 genes. It was also found that all humans share about 99.9 per cent of their DNA. The complexity of this can be seen in figure 2.51.

As a result of the HGP, we now know the number, location, and sequence of human genes. This new knowledge may lead to developments in the diagnosis and treatment of genetic diseases, and in our construction of evolutionary relationships between organisms. But is there also cause for concern? Who will have access to the information and how will it be regulated?

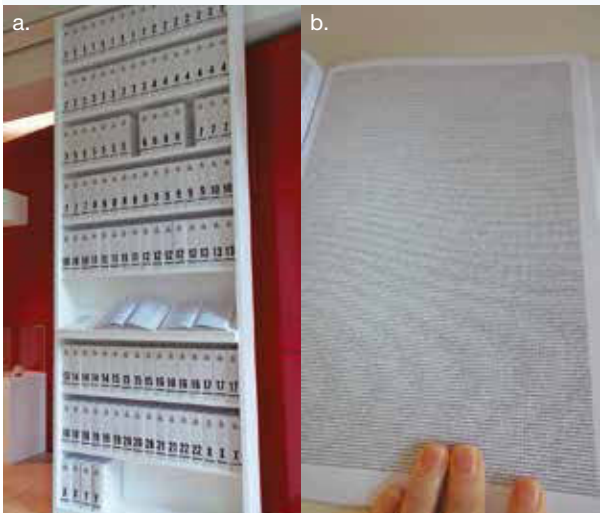

FIGURE 2.51 **a.** The print-out of the HGP in the Wellcome Collection's 'Medicine Now' exhibition contains 116 volumes. **b.** One page from the chromosome 6 volume. Note the very small typeface.

DISCUSSION

Now that the human genome has been sequenced, it poses many different questions, such as those outlined in figure 2.52.

Discuss your ideas around each of these questions.

What are some other considerations that should be made around benefits and possible issues around the sequencing of the genome?

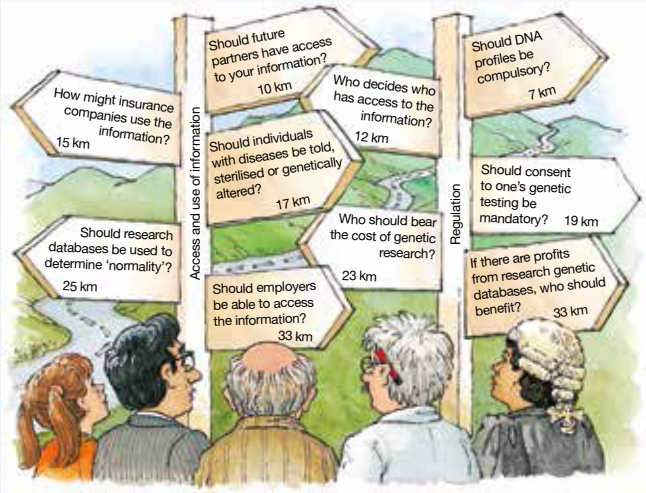

FIGURE 2.52 Different issues are related to sequencing the genome

2.6.5 We've all got genomes!

Sequencing a genome can be costly, so not all organisms have been sequenced. Often the decision may be based on a commercial or research focus. After the sequence of the bases within the genome has been completed, computers are used to analyse it to identify the genes it contains. Although the bases within the sequences are universal (the same across all organisms), both the genome size and the number of genes it contains vary between organisms.

The study of various genomes has revealed that the same genes that cause a fly to be a fly are also used to make a human a human. Parts of our genome are virtually interchangeable with those of our close primate 'cousins' — with human and chimpanzee genomes differing less than 2 per cent. Rather than revealing the source of our diversity and uniqueness, knowledge of our genome has brought us closer to that of other life on Earth.

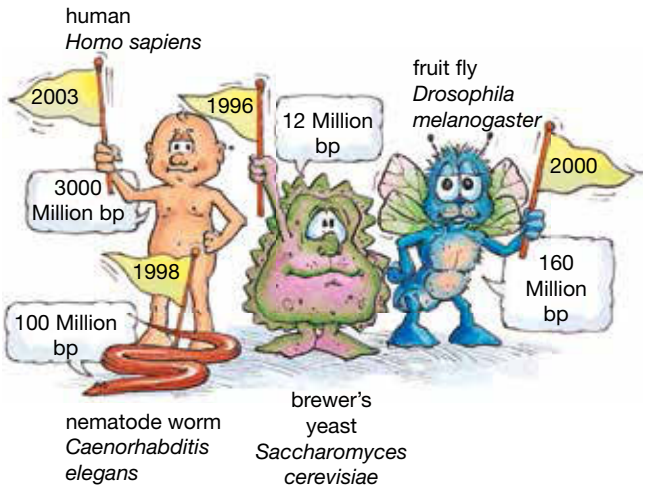

FIGURE 2.53 Comparing the genome sizes (and the year they were sequenced) of different species. What trends and patterns can you see?

DISCUSSION

Since mice and humans diverged from a common ancestor millions of years ago, most of the DNA that codes for functional genes has remained similar, whereas the non-coding DNA has mutated and is now extremely different. What might the purpose of this non-coding DNA be? Why do you think the functional genes remained similar?

genome maps maps that describe the order and spacing of genes on each chromosome

linkage analysis use of markers to scan the genome and map genes on chromosomes

2.6.6 What are genome maps?

Genome maps describe the order of genes and the spacing between them on each chromosome.

A team of scientists at the Walter and Eliza Hall Institute in Melbourne are using statistical models and fast computers to identify possible locations of particular genes within genomes. Information from families in the investigation is collected so that pedigrees can be constructed. They then use markers to scan the genome and perform a **linkage analysis** in their attempt to map the gene.

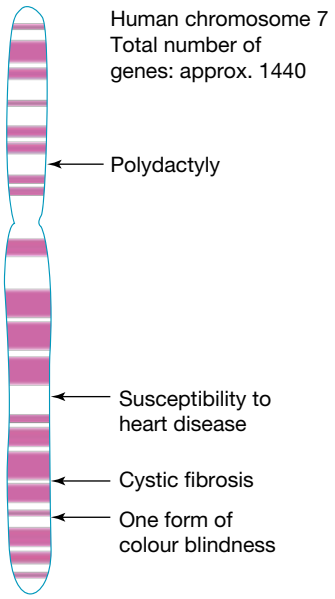

FIGURE 2.54 Some of the genes located on human chromosome 7

The locus for the cystic fibrosis gene is on chromosome 7. This chromosome is shown in figure 2.54. Polydactyly, cystic fibrosis and one form of colour blindness are linked genes — they are located on the same chromosome.

The team analyse the pedigree, trait and genotyping information using probability models that measure the significance of the linkage. Linkage analysis has already proved successful in mapping the genes for Huntington's disease, muscular dystrophy, and the breast cancer genes *BRCA1* and *BRCA2*.

SCIENCE AS A HUMAN ENDEAVOUR: Fast computers, statistical genetics and markers

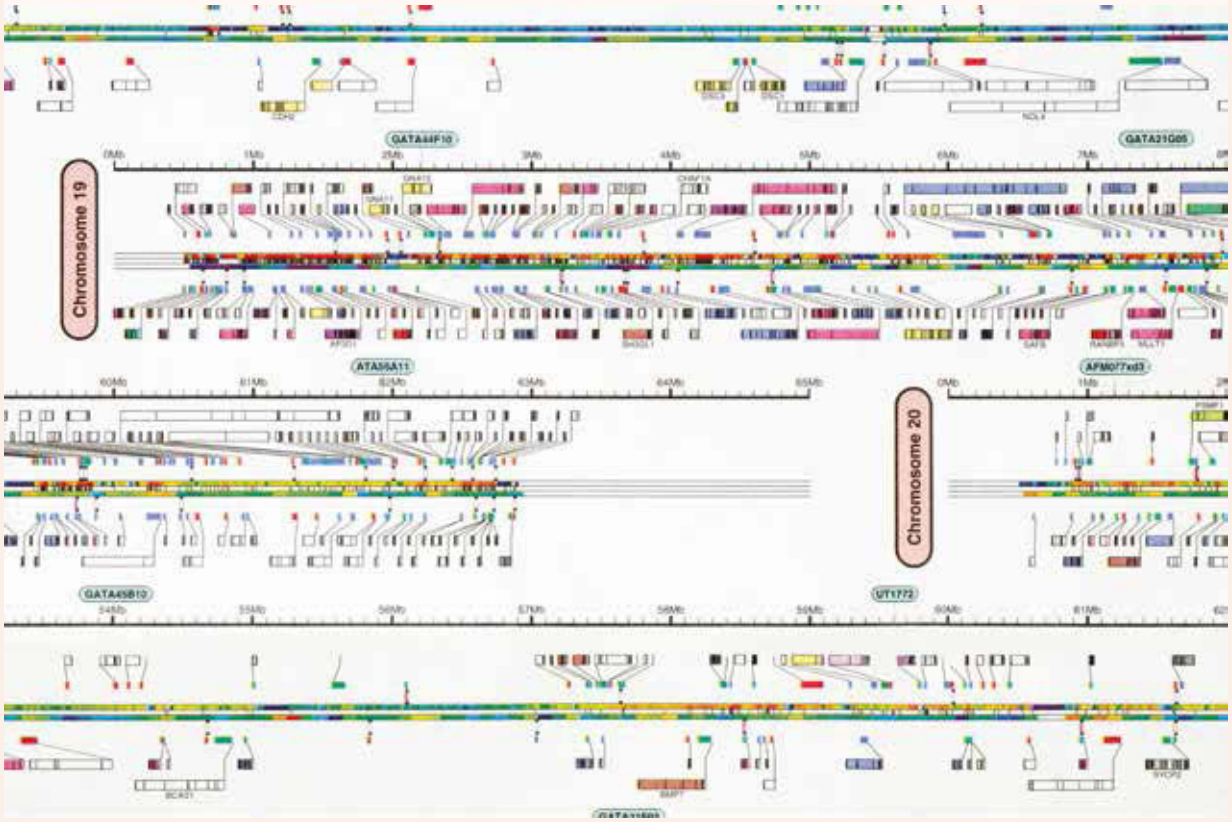

Statistical methods have been used to establish gene linkage and estimate recombination fractions (due to crossing over in meiosis) since the 1930s. British scientists Julia Bell and John Haldane were the first to establish linkage between haemophilia and colour blindness with X-linked genes in 1937, and Jan Mohr found linkage between blood group types on an autosome in 1954. Figure 2.55 shows genomes maps for human chromosomes 19 and 20.

FIGURE 2.55 Genome map of chromosome 19 and 20. One gene that can be seen is BCAS1, which codes for breast carcinoma-amplified sequence 1. This gene is often amplified in individuals with breast cancer.

Molecular markers — to map

It was not until around 1980 that DNA sequence differences were used as molecular markers. The combination of these new markers with the use of **restriction fragment length polymorphisms (RFLPs)**, new multi-locus mapping methods, suitable algorithms, and the affordability and availability of fast computers revolutionised human genetic mapping.

Polymerase chain reaction — to amplify

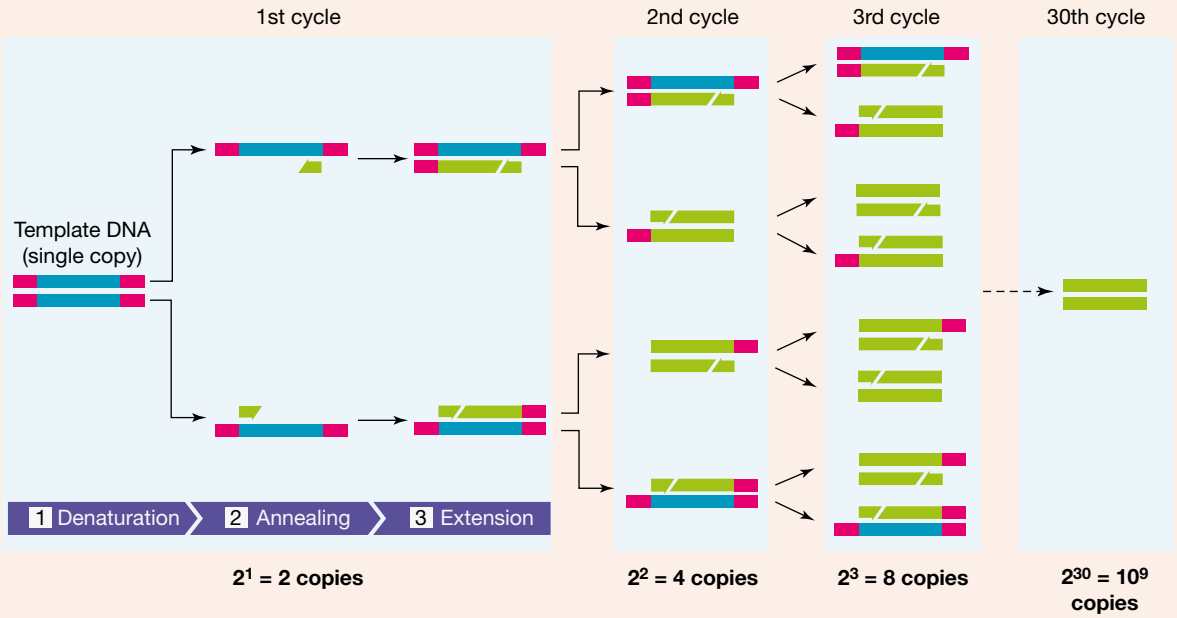

FIGURE 2.56 During PCR, DNA is doubled after every cycle

In the late 1980s, the **polymerase chain reaction (PCR)** technique was beginning to revolutionise **molecular genetics**. This technique enabled amplification of tiny amounts of DNA, increasing the amount and hence the depth to which it could be studied, including those associated with inherited diseases.

restriction fragment length polymorphisms (RFLPs) variations in the lengths of DNA fragments in individuals with different alleles of a gene

polymerase chain reaction (PCR) a process which amplifies small amounts of DNA

molecular genetics study of genetics at a molecular level

SNPs — more markers

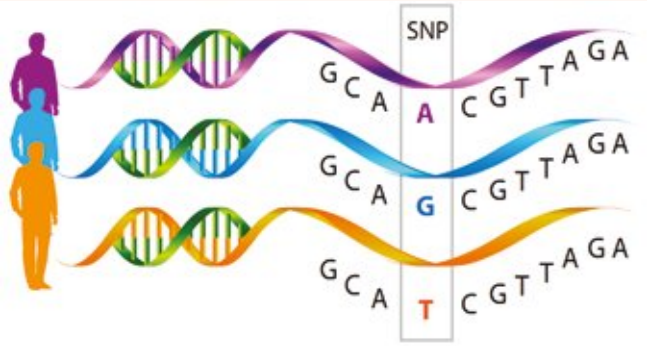

FIGURE 2.57 SNPs are single nucleotide substitutions.

More recent research has focused on **single nucleotide polymorphisms (SNPs)**. SNPs (pronounced 'snips') are variations in your genome in which a single nucleotide has been substituted. More than 10 million SNPs have already been mapped in the human genome.

With advances in technology, identification of SNPs within specific genes is becoming more accessible and affordable. This knowledge can be used to guide lifestyle and medical treatment choices. Who do you think should have access to this genetic information? How might others use it?

From HCG to International HapMap Project

The International HapMap Project aimed to describe patterns between human genetic variation, and health and disease. The HapMap is an abbreviation for 'haplotype map'. A haplotype is the inherited block of several SNPs (single nucleotide polymorphisms) together on a chromosome. The HapMap describes haplotypes, their locations in the genome and their frequency in different populations. A variety of other projects and research groups are now working with this aim. What will they discover and what impact will it have on your future?

2.6.7 Epigenetics

While the HGP and its technologies provided us with information about the sequence of DNA, it is only part of the story.

To understand more about its function, we may also need to know more about the DNA of our ancestors. Maybe environmental triggers can switch on or off particular genes? If some of these involve lifestyle triggers, could the events our ancestors experienced affect us? **Epigenetics** suggests that this may be the case.

single nucleotide polymorphisms (SNPs) genetic differences between individuals that can result from single base changes in their DNA sequences

epigenetics the study of the effect of the environment on the expression of genes

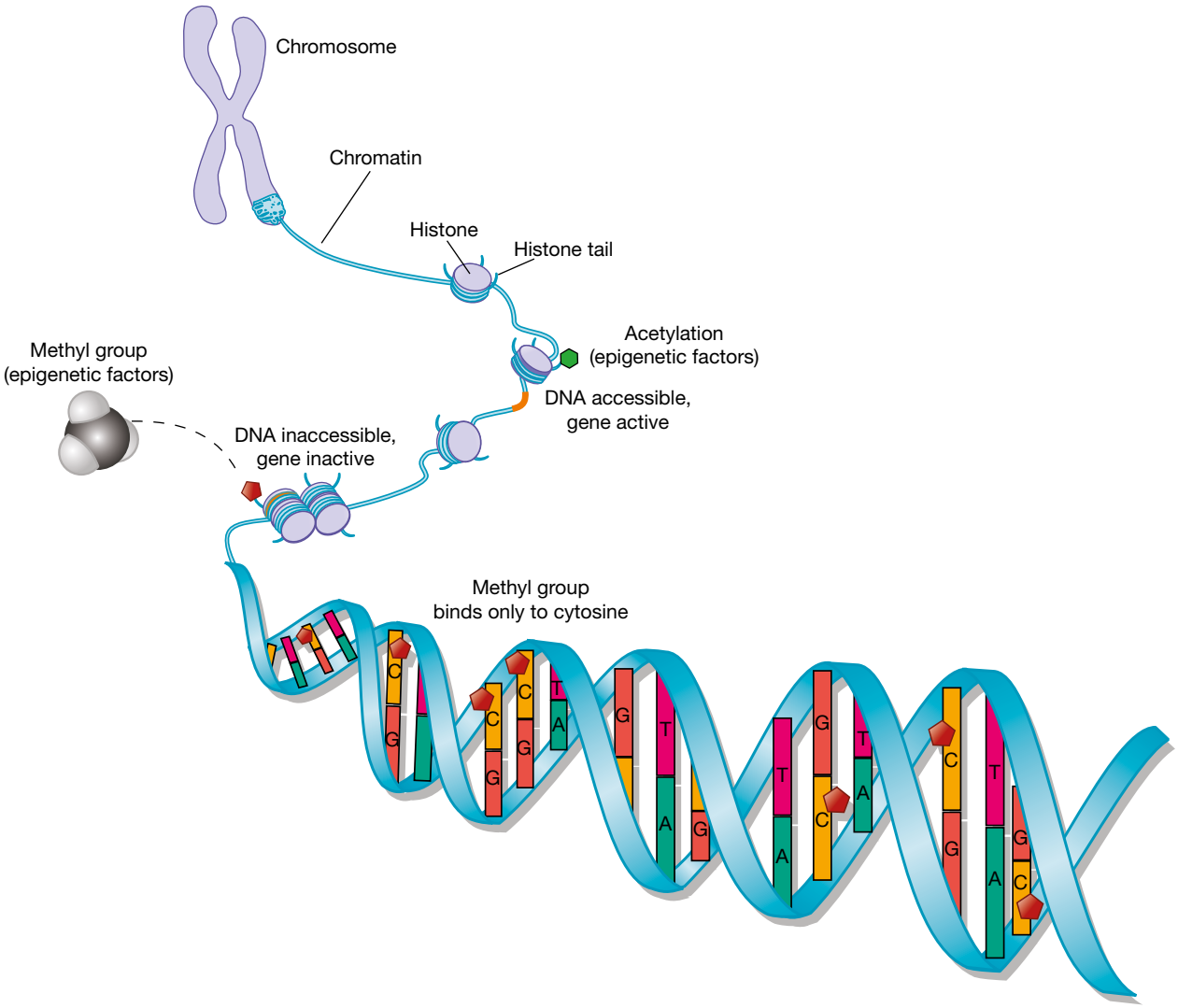

FIGURE 2.58 How various epigenetics factors affect the expression of genes

Epigenetics suggests that some environmental exposures or experiences may chemically modify your DNA by 'switching' it on or off, and that this modification can be inherited. For example, your great-grandmother may have experienced something that resulted in a gene being switched on (when it was previously switched off). This change could then have been inherited by the next generation.

DISCUSSION

Imagine that the results of a personal genome scan suggested that you have a 25 per cent chance of developing a particular disease.

1. If you were told that environmental factors (such as diet and exercise) were more important than possessing the gene for this disease, how would this affect your future lifestyle?
2. Share your decision and justification with others.

on Resources

Weblinks Epigenetic transformation — you are what your grandparents ate
The Human Genome Project

assesson Additional automatically marked question sets

2.6 Exercise

learnon

To answer questions online and to receive **immediate feedback** and **sample responses** for every question, go to your learnON title at www.jacplus.com.au.

Select your pathway

LEVEL 1	LEVEL 2	LEVEL 3
Questions	Questions	Questions
1, 5, 6	2, 4, 7, 8	3, 9, 10

Remember and understand

1. State whether the following statements are true or false. Rewrite any false statement to make it true.
   a. A genome is the complete complement of genetic material (in a haploid set of chromosomes) in a cell or organism.
   b. Variations in genetic sequences can affect not just what we look like but also our health.
   c. As a result of rapid advances in technology, the time and cost of the sequencing of genes has dramatically increased.
   d. Because each species has a unique genome, all humans have the same genome.
2. Match the term with its description in the following table.

Term	Description
a. Chromosome	A. A segment of double-stranded DNA that contains information that codes for the production of a particular protein
b. Epigenetics	B. More than 10 million of these variations in which a single nucleotide has been substituted have been mapped in the human genome
c. Gene	C. The complete complement of genetic material in a cell or organism
d. Genome	D. The structure on which genes are located
e. Genome maps	E. The study of genomes
f. Genomics	F. Theory that some environmental exposures or experiences may chemically modify your DNA by 'switching' it on or off, and that this modification can be inherited
g. PCR	G. These describe the order of genes and the spacing between them on each chromosome
h. SNPs	H. The technique used to amplify the amount of DNA

3. Describe the relationship between the following terms.
   a. Gene, genome, genomics, genome map
   b. Gene, gene sequencing, nucleotides, nitrogenous bases, DNA

Apply and analyse

4. SIS
   a. Describe three reasons the discoveries made in the Human Genome Project were important.
   b. Did the sequencing of the human genome answer our questions about why humans are unique? Explain.
   c. Now that the human genome has been mapped, suggest three questions that could be asked.
5. a. Explain the difference between genetics and epigenetics.
   b. Provide two examples of epigenetic changes in DNA.
   c. Can epigenetic changes be inherited? Explain your response.
6. If you have a high risk of dying from a genetic disorder in 15 years, who do you think should know about it? Justify your response.
7. SIS Different genetic instructions within and between species are due to different nucleotide sequences in their genes. The following table shows part of the sequences of different genes from various organisms.

TABLE Comparing a section of DNA in three different organisms

Type of organism	Section of gene sequence
Duck	TAG GGG TTG CAA TTC AGC ATA GGG ATC
Human	TTG TGG TTG CTT TTC ACC ATT GGG TTC
Bacteria	AAT GAA TGT AAC AGG GTT GAA TTA AAA

   a. Suggest how they are similar.
   b. Suggest how they are different.
   c. Suggest a reason for the similarities and differences.

Evaluate and create

8. Personal genome scans can provide a lot of information about your genetic disposition for particular diseases and disorders. They do not, however, always guarantee that you will develop the disease.
   a. Find out more about the relationship between genotype, phenotype and environmental factors.
   b. Find out how these factors relate to the use, accuracy and effectiveness of personal genome scans.
   c. Based on your research, suggest regulations around the use of these scans.
9. Guidelines have been developed for companies in the US that supply 'custom DNA' or DNA sequences to order. These guidelines have been introduced to make it harder for bioterrorists to build dangerous viruses as potential bioweapons. However, concern exists that, because these rules are voluntary and most custom DNA is made outside the US, they may have limited value.
   a. Find out more about custom DNA and bioterrorism or bioweapons and DNA, and explain how these relate to gene sequencing.
   b. Research the current guidelines or regulations for producing and selling 'custom DNA' and describe your findings.
10. SIS
   a. Three of the most common types of genetic ancestry testing for genealogy are Y chromosome testing, mitochondrial DNA testing and single nucleotide polymorphism testing (SNPs).
      i. What are SNPs and why might they be used in ancestry DNA tests?
      ii. Find out one reason you would use Y chromosome testing rather than mitochondrial DNA testing.
   b. Ancestry DNA, My Heritage DNA, 23 and Me and Family Tree DNA are four companies that offer DNA testing kits for the purpose of exploring ethnicity and family matches.
      i. Research one of these companies and the DNA testing that they offer.
      ii. If you were to be DNA tested, which company would you choose? Justify your choice.
      iii. Create a PMI around the use of DNA testing kits.
      iv. What is your opinion on the use of genetic genealogy?

Fully worked solutions and sample responses are available in your digital formats.

2.7 Dividing to multiply through cell division

LEARNING INTENTION

At the end of this subtopic you will be able to differentiate between the two types of cell division, mitosis, and meiosis, and be able to explain the importance of the role of meiosis in ensuring variation.

All cells arise from pre-existing cells. That's pretty amazing when you really think about it! This means that all organisms living today originated from cells from the past. The cells you are made up of come from an unbroken line of cells. Where, when and who did your original cell come from?

2.7.1 Cell division in eukaryotes

Scientists are still grappling with many questions about the origin of life. Maybe you will be the one to shed new light on some possible answers in the future? What we do know, however, is there are two key types of cell division.

- Mitosis is the type of cell division involved in growth, development, and repair of tissues. Some eukaryotic organisms also use mitosis for **asexual reproduction**.
- Organisms that use **sexual reproduction** to reproduce use another type of cell division in their reproductive process called meiosis.

asexual reproduction
reproduction that does not involve fusion of sex cells (gametes)

sexual reproduction
reproduction that involves the joining together of male and female gametes

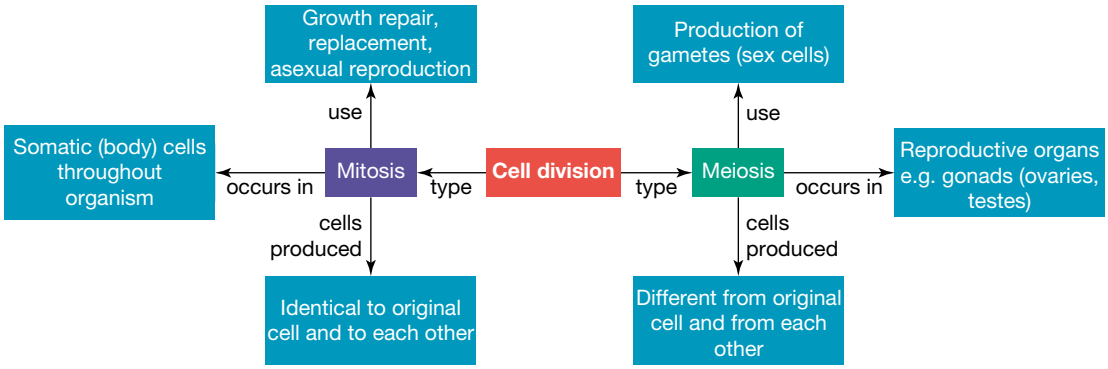

FIGURE 2.59 Mitosis and meiosis are two types of cell division.

2.7.2 Nucleus, chromosomes and DNA

As outlined in subtopic 2.2, all eukaryotic cells have a nucleus, which contains genetic information with instructions that are necessary to keep the cell (and organism) alive. This information is contained in structures called chromosomes, which are made up of a chemical called deoxyribonucleic acid (DNA) wrapped around protein called histones, which allows for DNA to be tightly packed.

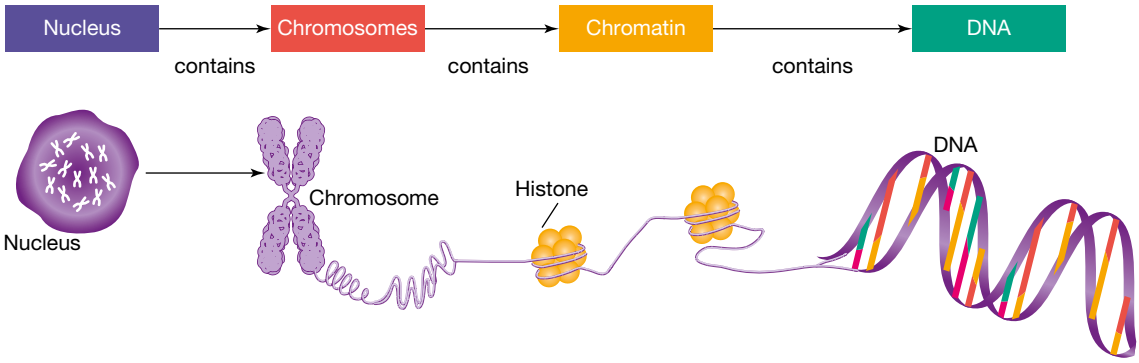

FIGURE 2.60 DNA is contained in the chromosomes, which are located in the nuclei of cells.

Counting chromosomes

Within the somatic cells (or body cells) of an organism is usually a particular number of chromosomes that is characteristic for that species.

In humans, the total number of chromosomes in a somatic cell is 46. These chromosomes appear as 23 pairs in each cell. The term describing chromosomes in pairs is **diploid**, because of the two sets of chromosomes.

Our gametes (or sex cells), however, contain only one set of chromosomes. They are referred to as being haploid.

You may see the symbol n used to identify the haploid number. The diploid number would be identified as $2n$.

In humans and many other organisms, our diploid cells are produced through mitosis and our haploid cells are produced through meiosis.

diploid the possession of two copies of each chromosome in a cell

clones genetically identical copies

2.7.3 Mitosis

What happens when skin wears away and damaged tissues need repairing? How do seedlings grow into giant trees? How did you get to be so big?

Throughout the life of multicellular organisms, mitosis is the type of cell division that is used for:

- growth
- replacement
- repair
- asexual reproduction.

Mitosis involves division of the nucleus. The cells produced by mitosis are genetically identical to each other and to the original cell. They have the same number of chromosomes and DNA instructions. Because they have identical genetic information, they are described as being **clones** of each other.

FIGURE 2.61 Eukaryotic unicellular organisms such as **a.** *Amoeba* and **b.** *Euglena* divide by binary fission involving mitosis. Unlike meiosis, mitosis produces identical cells.

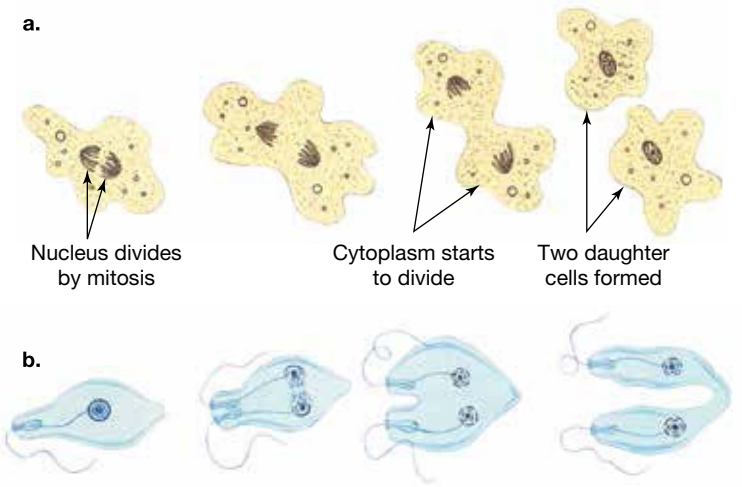

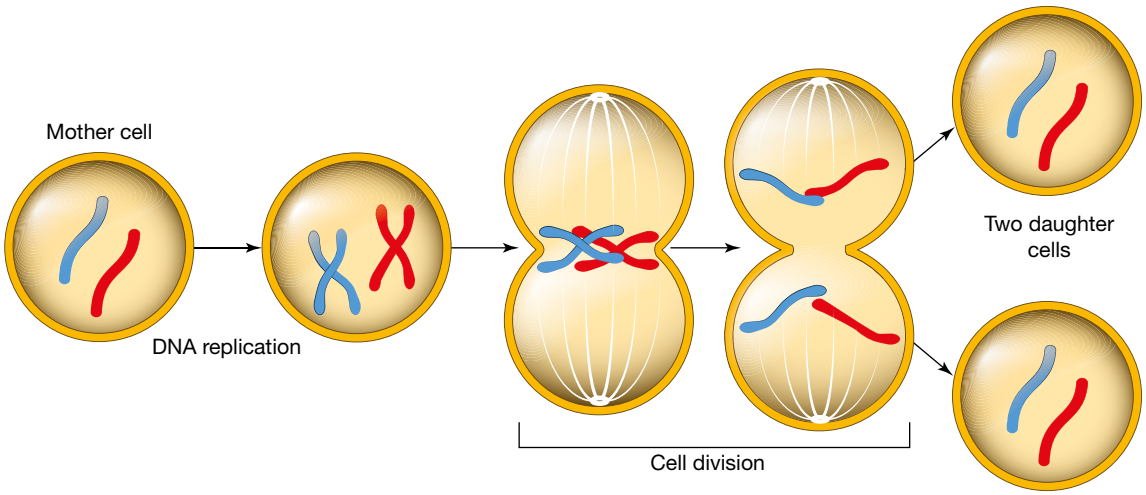

FIGURE 2.62 Mitosis results in the production of identical daughter cells

Mitosis is an important part of the cell cycle. The cell cycle includes the following stages:

- *Interphase:* DNA replication occurs, alongside the growth of the cell, including replication of other organelles. During this stage, individual chromosomes cannot be seen under the microscope.
- *Mitosis:* The nucleus divides, and then each chromosome is split by the centromere. Mitosis is made up of:
  - Prophase: Chromatin condenses and chromosomes become visible. The nucleus disappears ('plump').
  - Metaphase: Chromosomes line up along the middle of the cell at the equatorial plate ('middle').
  - Anaphase: Identical chromatids separate and each move to an opposite side of the cell ('away').
  - Telophase: Nuclear membranes reform around the chromatids ('two').
- *Cytokinesis:* The cytoplasm splits, leading to the formation of two identical daughter cells. This involves the cell membrane pinching inwards so that a new membrane is formed, dividing the cell in two. In plate cells, a cell wall is also formed using a cell plate.

ewbk-5360

int-8128

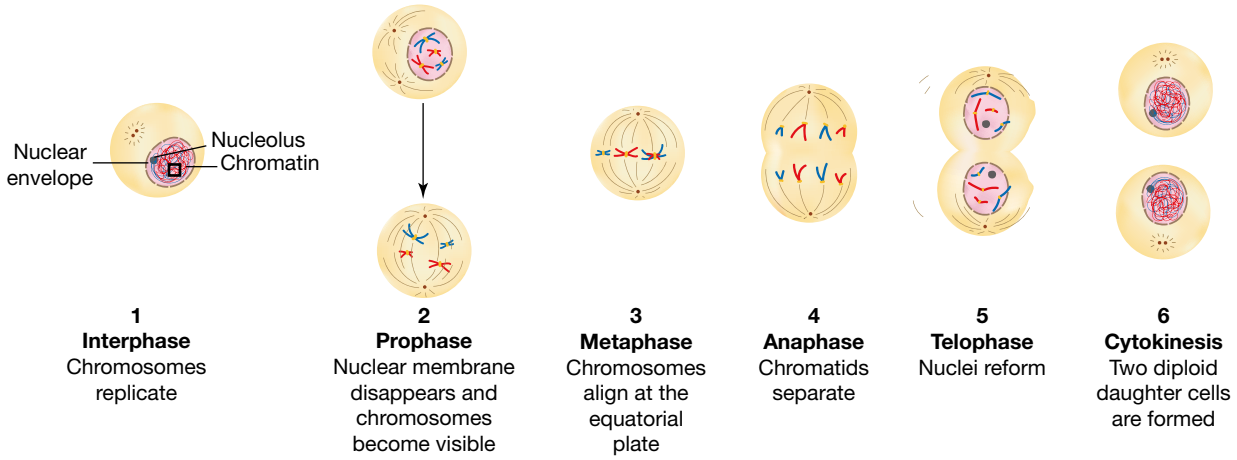

FIGURE 2.63 The stages of the cell cycle, including interphase, when DNA is replicated, and mitosis, when the nucleus divides

elog-0697

INVESTIGATION 2.4

Observing cell division

Aim

To observe the stages of mitosis under the microscope

Materials

- Light microscope
- Prepared slides of cells undergoing mitosis

Method

1. Collect slides of cells under mitosis.
2. Place a slide on the light microscope, starting on the lowest magnification.
3.

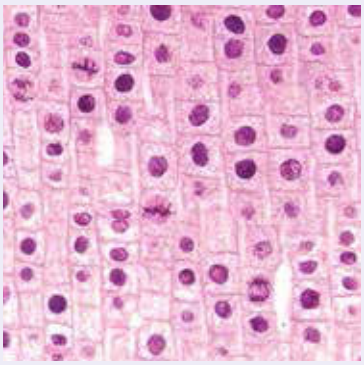

Focus the cells and try to find an area where lots of different stages of mitosis are visible (like the image shown). The best area to look at is usually a region of high growth, such as the growing tip of a plant.
4. Sketch your observations in your results. *Note:* if your equipment allows, you may take a photo of your results (through the microscope lens) instead of sketching, and attach this to your report.
5. Increase the magnification and focus the cells. Sketch your observations. Label different mitotic stages you can see.
6. Increase the magnification one more time and focus the cells and sketch your observations (this higher magnification can be harder to focus, so continue to use the fine focus knob to assist).

Results

Sketch and label the observed cells at each of the magnifications.
When sketching:

- List the magnification and include a title.
- Use a pencil to draw and a ruler for labelling.
- Do not shade or colour your image.

Remember, you do not have to draw every single cell; you may just choose a section of the image to draw.

Discussion

1. What stage were most of the cells in? Why do you think this is?
2. Compare your results to another member of your class. Did you receive similar results?
3. What proportion of your cells were in the following stages?
   a. Interphase
   b. Prophase
   c. Metaphase
   d. Anaphase
   e. Telophase

Conclusion

Write a clear conclusion, outlining your observations in this investigation.

on Resources

eWorkbook	Mitosis (ewbk-5362)
Video eLessons	Amoeba (eles-2694) Euglena (eles-2695) Stages of mitosis (eles-4215)
Interactivities	Mitosis (int-3027) The stages of mitosis (int-3028)

2.7.4 Meiosis

Why do gametes only have one set of chromosomes? If they didn't, each time the egg and sperm nuclei combined during fertilisation, the number of chromosomes in the next generation of cells would double! (For example, if each gamete had 46 chromosomes, the resulting cell after fertilisation would have 92 chromosomes.)

Meiosis is the kind of nuclear division that prevents the doubling of chromosomes at fertilisation. It is a process in which the chromosome number is halved. As such, it is often referred to as a reduction division.

In humans, this means the parent cell that is to undergo meiosis would initially be diploid ($2n$) and the resulting daughter cells or gametes produced by meiosis would be haploid (n).

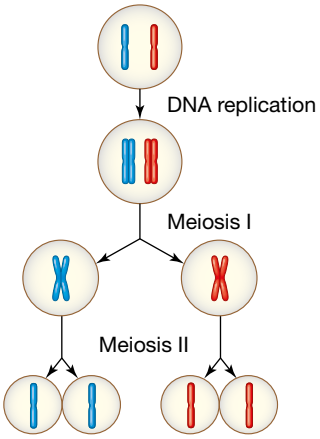

FIGURE 2.64 The two stages of meiosis

Meiosis is made up of two main stages, as outlined in figure 2.64:

- Meiosis I (the first division), in which homologous chromosomes are separated. (An homologous pair is a matching set of chromosomes; for example, the two copies of chromosome 1 are homologous.)
- Meiosis II (the second division), in which sister chromatids are separated (in a similar way to mitosis).

Meiosis I

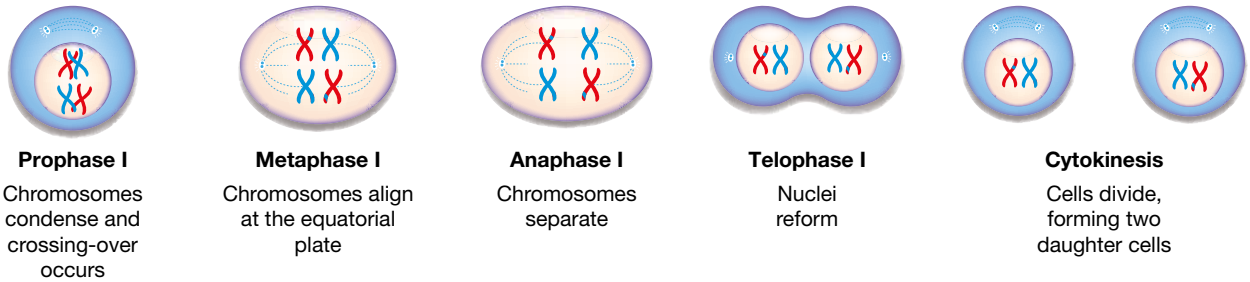

FIGURE 2.65 The first division in meiosis I

At the start of meiosis I, interphase occurs, and DNA is replicated.

Following DNA replication, the following stages occur in meiosis I.

- *Prophase I:* Chromosomes condense and become visible. The nuclear membrane disappears. Chromosomes find their homologous pair. (A special process known as crossing-over can also occur in which chromosomes may swap sections of DNA.)
- *Metaphase I:* Chromosomes line up in their homologous pairs at the equatorial plate.
- *Anaphase I:* The homologous pairs separate to opposite sides of the cell.
- *Telophase I:* The nuclei in the two new cells reforms.
- *Cytokinesis:* The cells split into two cells. These cells are now haploid (half the chromosome number).

Meiosis II

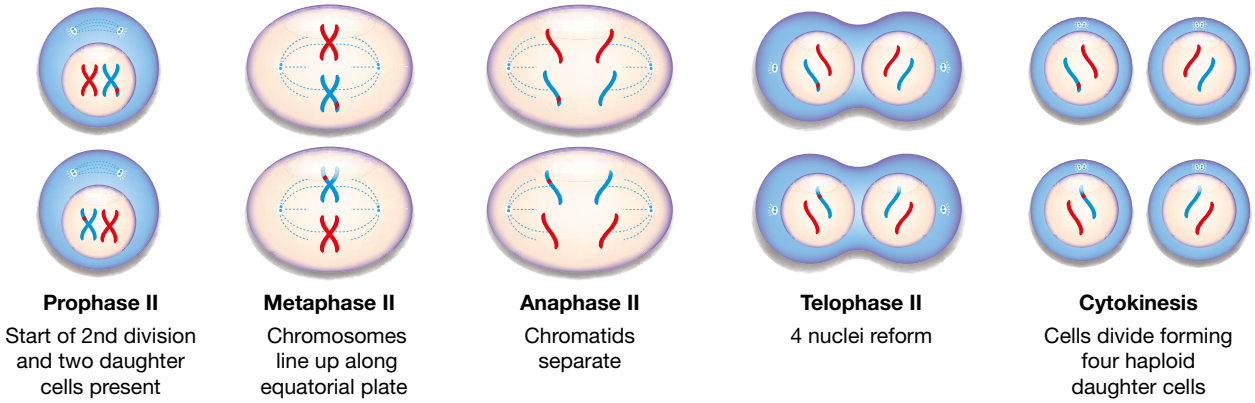

FIGURE 2.66 The second division in meiosis II

After meiosis I (shown in figure 2.65), the next stage is meiosis II. This is similar to mitosis, in which chromosomes separate at the centromere and split into two chromatids.

It is important to note that homologous pairs are no longer present (because each member of each homologous pair is in separate cells).

Because chromosomes are already in their replicated form, interphase does not occur.

The following stages occur in meiosis II.

- *Prophase II:* Chromatin condenses and chromosomes become visible. The nucleus disappears.
- *Metaphase II:* Chromosomes line up along the middle of the cell at the equatorial plate.
- *Anaphase II:* Identical chromatids separate and each move to an opposite side of the cell.
- *Telophase II:* Nuclear membranes reform around the chromatids.
- *Cytokinesis:* The cytoplasm splits, leading to four daughter cells being formed.

ACTIVITY: Remembering the stages

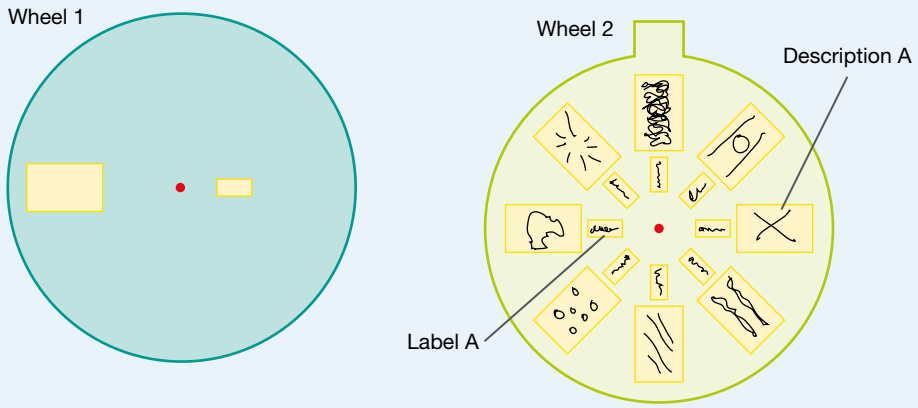

FIGURE 2.67 An example of a peep wheel, in which wheel 1 is placed on top of wheel 2 (yellow sections in wheel 1 should be cut out)

Construct a model or a 'peep wheel' that shows the different stages of either mitosis or meiosis.

on Resources

eWorkbooks	Meiosis (ewbk-5366)
	Labelling the stages of meiosis (ewbk-5364)
Video eLesson	Stages of meiosis (eles-4216)
Interactivity	Labelling the stages of meiosis (int-8129)

2.7.5 Meiosis mix-up and variation

Each parent produces gametes by the process of meiosis. Within each gamete are chromosomes from each parent. Chromosomes carried in the sperm and inherited from the father are referred to as **paternal chromosomes**, and chromosomes from the ovum and inherited from the mother are referred to as **maternal chromosomes**.

Meiosis provides sexually reproducing organisms with a source of **variation**. Variation within a species can provide some individuals with an increased chance of surviving over others. Depending on the environment and selection pressures at a particular time, different variations may be advantageous. High variation among individuals will increase the chance that some will survive to reproduce. This improves the chances of the species surviving.

paternal chromosomes chromosomes carried in the sperm

maternal chromosomes chromosomes from the ovum

variation differences between cells or organisms

This variation occurs through meiosis due to:

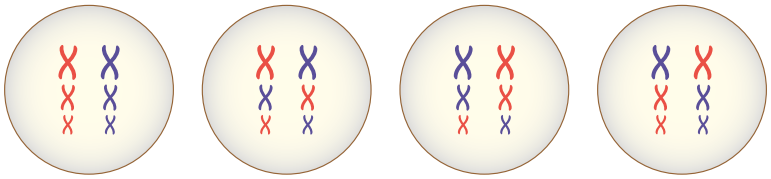

FIGURE 2.68 The different ways that three pairs of homologous chromosomes can line up in meiosis

- *Independent assortment:* The way in which chromosomes line up during metaphase I of meiosis is random. Imagine three pairs of chromosomes — half of these came from your father and half came from your mother. They may line up differently, as seen in figure 2.68.

Given that humans have 23 pairs of chromosomes, there are around 8 388 608 (2^{23}) different possible ways to divide up these chromosomes into each type of gamete.

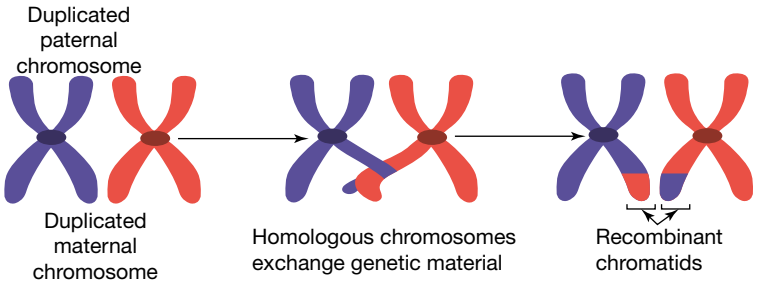

FIGURE 2.69 Crossing over results in the swapping of genetic material between homologous chromosomes

- *Crossing over:* Homologous chromosomes exchange genetic material during meiosis I. This results in a section of one chromosome swapping its genetic information with another. For example, genes that were once on a paternal chromosome can be transferred or crossed over onto a maternal chromosome and vice versa.

2.7.6 Fertilisation

In humans, fertilisation occurs when a haploid gamete from each parent fuses together to form a diploid zygote. But which sperm will fertilise the ovum? The identity of the lucky sperm that will contribute its genetic information to the next generation depends largely on chance.

Depending on which sperm fertilises the egg, many different genetic combinations are possible. This is another source of genetic variation that can give sexually reproducing organisms an increased chance of survival.

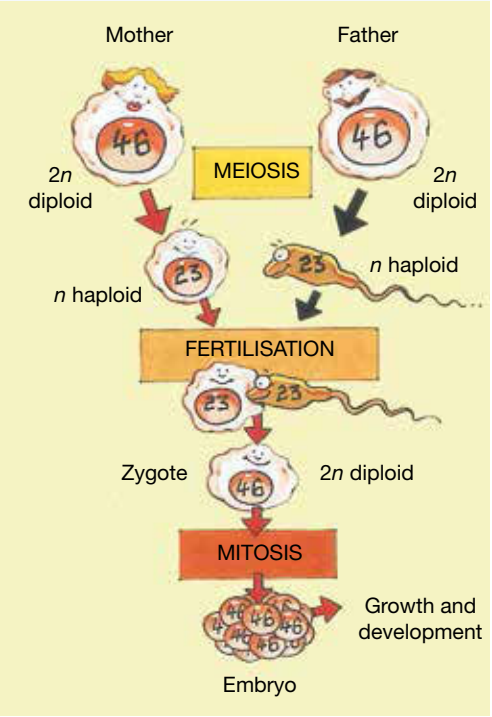

FIGURE 2.70 Fertilisation and the link between mitosis and meiosis

The zygote contains 23 paternal chromosomes from its father and 23 maternal chromosomes from its mother. Each pair of chromosomes will consist of a chromosome from each parent. The zygote divides rapidly by mitosis to form an embryo that will also use this type of cell division to develop and grow. Each time this process occurs, cells with this complete new set of chromosomes are produced.

You are a product of both meiosis and mitosis.

CASE STUDY: Boy or girl?

When a friend or family member is expecting a baby, one of the first questions people wonder or ask is whether it will be a boy or a girl. Probability suggests a 50 per cent chance either way.

Human somatic cells contain 22 pairs of autosomes and a pair of sex chromosomes. The sex chromosome difference is abbreviated, so that females are described as being XX and males as being XY.

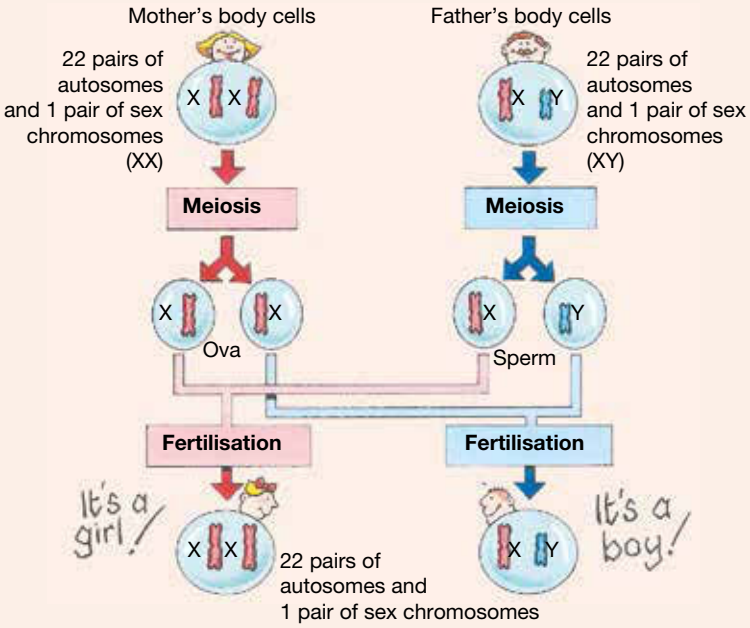

FIGURE 2.71 Is the mother or father the key determiner of the gender of the child?

As a result of meiosis, gametes will contain only one sex chromosome. Human females (XX) can only produce gametes that contain an X chromosome. Human males (XY), however, will produce half of their gametes with an X chromosome and the other half with a Y chromosome. So, if a gamete containing a Y chromosome fuses with the ovum (which contains an X chromosome), the resulting zygote will be male (XY). Likewise, if the ovum is fertilised by an X-carrying gamete, then a female (XX) will result. This is shown in figure 2.71.

CASE STUDY: Twins — or more!

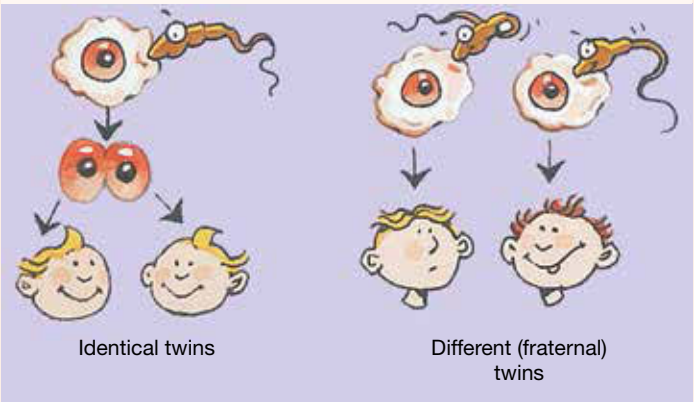

FIGURE 2.72 Identical or fraternal twins — one sperm or more?

Sometimes in the very early stages of division following fertilisation, clusters of a few cells develop into two separate individuals. If this happens, identical twins result because each cluster has the same genetic make-up as the other.

Usually, only one ovum is released at a time. However, if several are released, twins can result from fertilisation by different sperm. In this case, the babies are not identical because they have different genetic make-ups.

EXTENSION: Gender-determining factors in other species

The gender-determining factors of other animals can be quite different from those of humans. In birds, for example, it is the female that has different sex chromosomes, Z and W, and the male has two Z chromosomes. In some reptiles, gender is determined by the temperature at which the egg is kept rather than chromosomes. The temperature of the sand in which some crocodiles and turtles bury their eggs can determine whether the offspring will be male or female. The gender of brush turkey chicks is also determined partly by temperature.

elog-0699

INVESTIGATION 2.5

What's the chance?

Aim

To simulate the chance of a male or female being conceived at fertilisation

Materials

- 20-cent coin

Method

1. After reading the instructions and before you carry out the experiment, write a clear hypothesis, predicting the number of times you will toss heads and the number of times you will toss tails.

TABLE A comparison of the times heads or tails were recorded when a coin was tossed 50 times

	Number of heads	Percentage of heads	Number of tails	Percentage of tails
Individual tosses				
Combined class result				

2. Toss a coin 50 times and record your results.

Results

1. Count the number of heads and tails and record the data in a table like the following.
2. Calculate the percentage chance of obtaining heads and the percentage chance of obtaining tails.
3. Combine the results of the whole class and calculate the percentage chance of obtaining heads and tails.
4. Draw a graph of your results.

Discussion

1. Analyse your data.
   a. Was your prediction supported or not?
   b. Were the percentage results obtained for 50 tosses the same as or different from the total class results? Suggest reasons for the similarities or differences.
2. If you tossed a coin 1000 times, would you obtain similar results?
3. What is the chance of obtaining heads each time you toss the coin?
4. If heads represented a sperm carrying an X chromosome and tails represented a sperm carrying a Y chromosome, suggest how this activity could link to the chances of a male or female baby being conceived.
5. Suggest a strength, a limitation and an improvement for this investigation.

Conclusion

Summarise your findings relating them to your aim.

on Resources

assesson Additional automatically marked question sets

2.7 Exercise

learnon

To answer questions online and to receive **immediate feedback** and **sample responses** for every question, go to your learnON title at www.jacplus.com.au.

Select your pathway

LEVEL 1	LEVEL 2	LEVEL 3
Questions	Questions	Questions
1, 2, 5, 9, 10, 15	3, 4, 7, 11, 14, 16	6, 8, 12, 13, 17, 18

Remember and understand

1. State whether the following statements are true or false. Rewrite any false statement to make it true.
   a. All cells come from pre-existing cells.
   b. Cells produced by mitosis are genetically identical to each other and to the parent cell.
   c. Mitosis involves division of the cytoplasm whereas cytokinesis involved division of the nucleus.
   d. Meiosis prevents the doubling of chromosomes at fertilisation because it produces cells with half the chromosome number of the original cell.
   e. Variation within a species can provide some individuals with an increased chance of surviving over others.
   f. Little to no variation among individuals within a species improves the chances of the species surviving.
   g. One way in which meiosis increases variation in sexually reproducing organisms is in terms of the number of combinations in which chromosomes can be divided up into the gametes.
   h. Crossing over of genetic information between each pair of chromosomes in meiosis is a source of variation in a species.
2. Match the term with its description in the following table.

Term	Definition
a. Diploid	A. Cells with four sets of chromosomes
b. Fertilisation	B. Cells with one set of chromosomes (e.g. as in human gametes)
c. Gamete	C. Cells with two sets of chromosomes (e.g. as in human somatic cells)
d. Haploid	D. Reduces the number of chromosomes in the daughter cells by half that of the parent cell
e. Meiosis	E. Sex cell
f. Mitosis	F. The fusion of gametes
g. Tetraploid	G. The result of two gametes fusing together
h. Zygote	H. Type of cell division important for growth, repair and replacement

3. List two differences between sexual and asexual reproduction.
4. State the names of the two main types of cell division. Explain why each is used.
5. a. List three functions of mitosis.
   b. Describe the features of the cells produced by mitosis.
6. Copy and complete the following table.

TABLE Comparison of meiosis and mitosis

Type of cell division	Why use it?	Where does it occur?	Features of cells produced
Mitosis			
Meiosis			

7. With the use of a diagram, explain how the sex of a human baby is determined.

Apply and analyse

8. Distinguish between the following pairs of terms.
   a. Cytokinesis and mitosis
   b. Prophase I and Prophase II
   c. Diploid and haploid
   d. Gamete and zygote
   e. Fertilisation and meiosis
   f. Somatic cells and gametes
9. If a woman has already given birth to three boys, what are the chances of her next child being a girl? Justify your response.
10. A few genetic traits, such as hairiness in ears, are due to genes carried on the Y chromosome. Would males and females have the same chance of having the trait? Justify your response.

11.

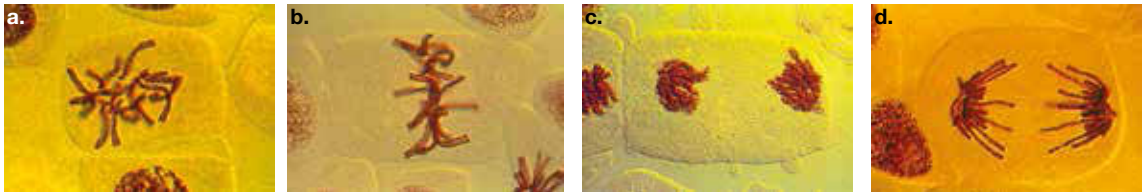

Figures a. to d. show bluebell cells in various stages of mitosis.
    a. Suggest which order they should be placed in.
    b. Describe what is happening at each stage of mitosis.

12. SIS Using the following table, suggest the possible effect of increasing global temperatures on turtles, crocodiles and lizards.

TABLE Temperature control of sex in some reptiles

Reptile	Cold 20–27 °C	Warm 28–29 °C	Hot > 30 °C
Turtle	Male	Male or female	Female
Crocodile	Female	Male	Female
Lizard	Female	Male or female	Male

Evaluate and create

13. The kind of job a man does can affect whether he produces more or less Y sperm or any sperm at all. Chemicals and hormones washed into waterways or used in producing food can affect fertility. Research an example of an environmental impact on fertility and report your findings. Make sure you quote the sources of your information.
14. In many cultures throughout history, a woman has been blamed for not producing sons and has been divorced. From a biological point of view, could this be justified? Explain your answer.
15.

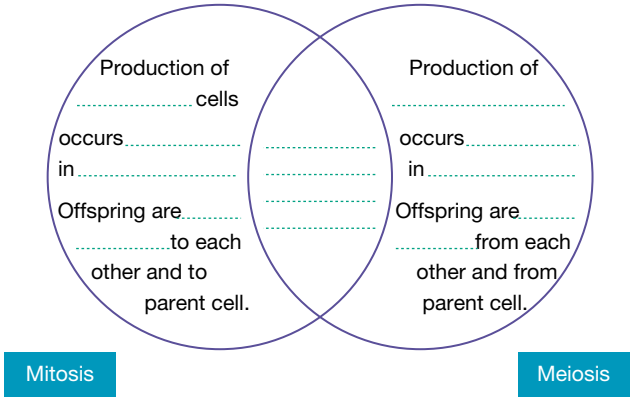

Copy and complete the following Venn diagram, choosing from the following terms: somatic, only, body, gonads, gametes, anywhere, different, identical, chromosomes, cell division, eukaryotes.

16. The Y chromosomes of human males are shorter than the X chromosomes. Would the same number of genes be carried by both chromosomes? Justify your response with clear examples.
17. SIS a. How many sets of chromosomes do you think an organism would have if it was identified as 4*n* and tetraploid?
    b. Outline an investigation you may conduct to determine if an organism is tetraploid.
18. a. Create a model to allow you to describe each stage of meiosis.
    b. Explain why interphase only occurs before meiosis I and not meiosis II.

Fully worked solutions and sample responses are in your digital formats.

2.8 Passing on genes to the next generation

LEARNING INTENTION

At the end of this subtopic you will be able to describe patterns of inheritance of simple dominant/recessive characteristics through generations of a family.

2.8.1 From one generation to the next

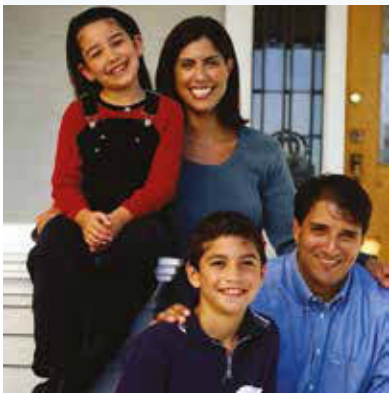

FIGURE 2.73 Traits are passed on between generations.

Have you ever browsed through the family photo album and looked at family members at different ages? Did any look like you? Which features do you share with them? Do certain characteristics seem to appear and disappear from one generation to the next? How could this happen?

The passing on of characteristics from one generation to the next is called **inheritance**. The study of inheritance involves a branch of science called **genetics**.

These characteristics or features are examples of your **phenotype**.

Your phenotype is determined by both your **genotype** and your environment. Your genotype is determined by genetic information in the chromosomes that you received in the gametes of your parents.

2.8.2 It's not all about your genes!

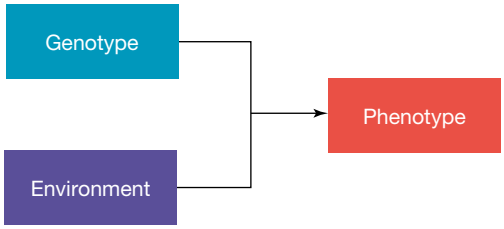

FIGURE 2.74 Phenotypes are influenced by genotype and environment.

Environmental factors contribute to characteristics that make up your phenotype. Your weight, for example, although influenced by genetic factors, is also influenced by what you eat and how active you are. Exposure to and use of chemicals in your environment (such as pollution, hair dyes, tanning lotions and make-up), stress, intensity of sunlight and temperature ranges are other examples of environmental factors that can contribute to your phenotype.

inheritance genetic transmission of characteristics from parents to offspring

genetics study of inheritance

phenotype characteristics or traits expressed by an organism

genotype genetic instructions (contained in DNA) inherited from parents at a particular gene locus

elog-0701

INVESTIGATION 2.6

How does the environment affect phenotype?

Aim

To determine how the environment affects the phenotypes in plants

Materials

- 10 seedlings grown from cuttings of the same plant
- potting mix in two small pots

Method

1. Write a clear hypothesis for this investigation
2. Plant five of the seedlings in pot A and five in pot B.
3. Place pot A in a dark cupboard and pot B near a window.
4. Leave the plants undisturbed for two weeks. Water both pots when necessary. Ensure you use the same amount of water for both plants. After two weeks compare the plants in both pots.

Results

Copy and complete the following table.

TABLE Observations of seedlings in a pot in darkness (pot A) and a pot near a window (pot B)

	Pot A	Pot B
Number of seedlings that are still alive		
Colour of leaves		
Average height of seedlings		
Average number of leaves per seedling		

Discussion

1. Explain how you calculated the average number of leaves and the average height of the seedlings.
2. Answer the following for this experiment.
   a. What is the independent variable?
   b. What is the dependent variable?
   c. Which environmental factors were controlled?
3. Why is it important to use seedlings grown from cuttings of the same plant for this experiment?
4. Why were five seedlings planted in each pot?
5. Construct graphs of your data.
6. Comment on observed patterns in your data.
7. Explain why this experiment demonstrates that environmental factors play a part in determining the phenotype of an organism.

Conclusion

Write a clear conclusion for your experiment, referring back to your aim and hypothesis.

elog-0703

INVESTIGATION 2.7

Genetics database

Aim

To increase awareness of a variety of inherited traits

Method

Explore the phenotypes for the different traits of ten classmates. You may need to refer to the pictures provided to work out what each characteristic means.

Results

Copy and complete the following table. Enter data for ten students in the table (add in some more columns to allow for this).

TABLE Genetics database observations

Name of student				
Widow's peak?				
Right thumb over left when clasping hands?				
Cleft chin?				
Right handed?				
Ear lobes attached?				
Freckles?				
Gap between front teeth?				
Hair naturally straight?				
Colour blind?				

a. Widow's peak
b. Straight hairline

a.

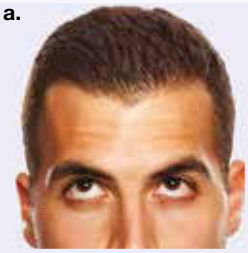

b.

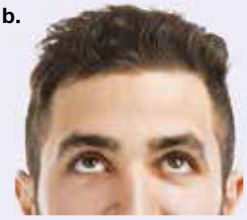

a. Unattached earlobes **b.** Attached earlobes

a.

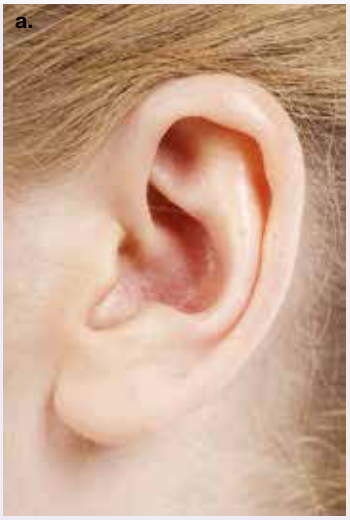

b.

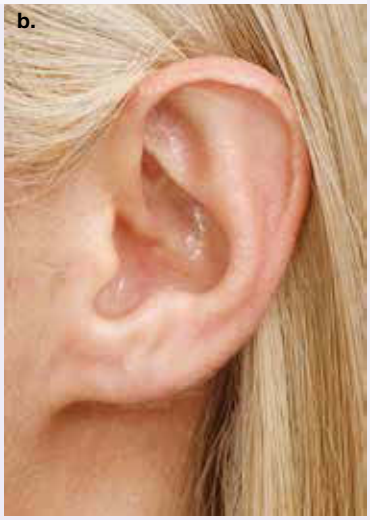

When you clasp your hands, is your right or left thumb on top?

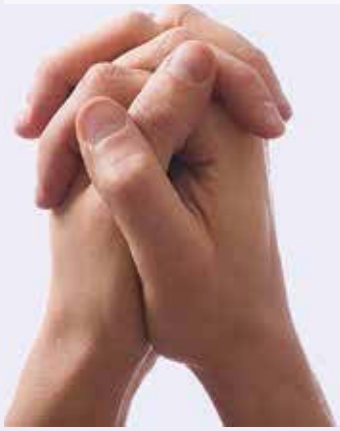

If you cannot see the number 47 you could be colour blind.

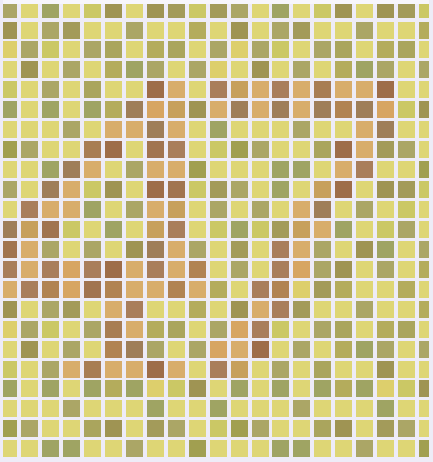

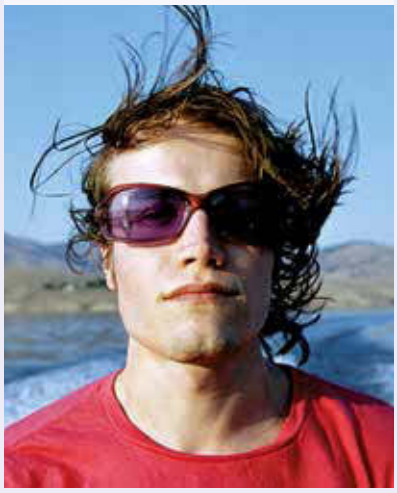

Do you have a cleft chin?

Discussion

1. The database you have created contains only a small amount of data so you do not need to set up a query to search for particular data to save time. (It would probably take you more time to set up the query than it would take to look through the data manually!) Can you think of examples of databases that contain so much information that it would take days to search the data manually?
2. Does your school keep a computerised database of student details? What type of information is kept in the database?

Conclusion

Write a conclusion for your investigation, linking this back to the aim.

2.8.3 A product of chance

The similarities and differences in how you look compared to your relatives are partly due to chance.

When fertilisation takes place, the zygote receives a pair of each set of chromosomes, the maternal and paternal chromosomes. Located within these chromosomes are the genes for particular characteristics.

These alternative forms or expressions of a gene are called **alleles**. You have a particular combination of alleles in your genotype (one allele is inherited from each parent). For example, in figure 2.75, the gene for eye colour is shown. Two variations of this are shown: blue or brown eyes. The different alleles of eye colour lead to these different traits and are represented using letters.

2.8.4 Recessive and dominant traits

The alleles and in turn the genotype an individual has determines the trait expressed. These traits can be **dominant** or **recessive**.

- A trait is dominant if at least one allele for the trait is present. If alleles for both the dominant and recessive traits are present for a gene, the dominant trait will be expressed (as it 'masks' the recessive trait).
- A trait is recessive if two copies of the allele for the trait are required for the trait to be expressed. If the allele for both a dominant and recessive trait is present, the recessive trait is hidden.

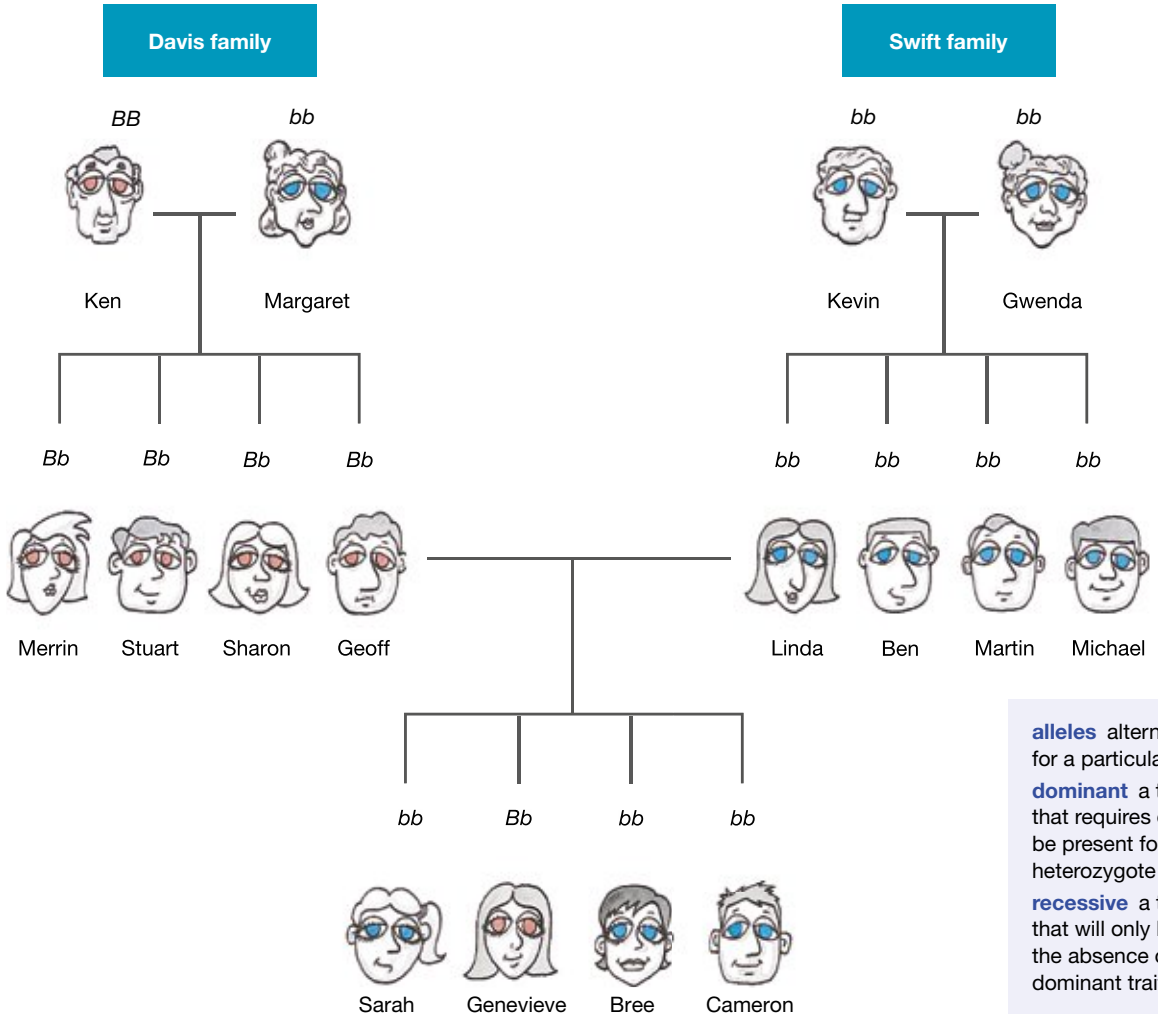

FIGURE 2.75 The inheritance of eye colour in a family

Each of these alleles is often represented using a letter. In the family generations diagram shown in figure 2.75, the expression of the gene for eye colour is shown. The allele for brown eyes is denoted as a capital letter *B*, because brown is the dominant trait. The allele for blue eyes has been denoted by a lower-case letter *b*, because this trait is recessive to the brown eye trait.

Let's look at this example in the Davis and Swift families in figure 2.75.

alleles alternate forms of a gene for a particular characteristic

dominant a trait (phenotype) that requires only one allele to be present for its expression in a heterozygote

recessive a trait (phenotype) that will only be expressed in the absence of the allele for the dominant trait

A common area of confusion and misconception around dominant and recessive comes into play when referring to alleles. Many resources incorrectly refer to a dominant or recessive allele.

In terms of biology, the expression of the genotype as a particular phenotype (the 'trait') is accepted as what is dominant or recessive, rather than the allele itself.

2.8.5 Mix and match

As previously outlined, the combination of the alleles that you have for a particular gene is called your genotype.

If your alleles for that gene are the same (for example, *BB* or *bb*), then you are described as **homozygous** (or pure breeding) and if they are different (for example, *Bb*), then you are **heterozygous** (or hybrid) for that trait.

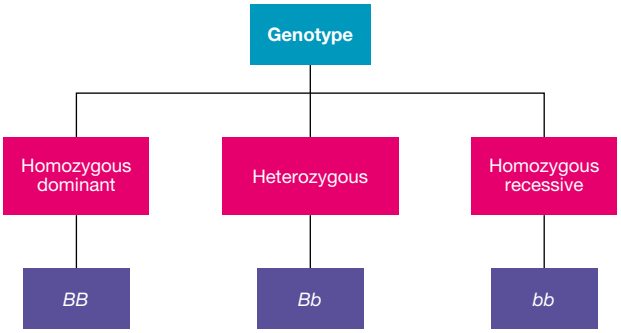

FIGURE 2.76 Different types of genotypes

A genotype of *BB* can be described as **homozygous dominant**, while a genotype of *bb* can be described as **homozygous recessive**.

In **complete dominance**, you can determine which trait is dominant by looking at the heterozygote. The trait the heterozygote expresses is the dominant trait.

homozygous a genotype in which the two alleles are identical

heterozygous a genotype in which the two alleles are different

homozygous dominant a genotype where both alleles for the dominant trait are present

homozygous recessive a genotype where both alleles for the recessive trait are present

complete dominance a type of inheritance where traits are either dominant or recessive

carrier an individual heterozygous for a characteristic who does not display the recessive trait

2.8.6 Are you a carrier?

If a person is heterozygous for a trait and possesses alleles for both the recessive and the dominant trait, the dominant trait will be expressed in the phenotype. The recessive phenotype will only be observed when the allele for the dominant trait is not present.

The term **carrier** is also used to describe someone who is heterozygous for a particular trait. People may not be aware they are the carrier of an allele for a recessive trait (such as blue eyes and red hair) because the trait does not show in their phenotype. They may, however, have children who show the recessive trait.

Can you suggest how two brown-eyed parents (dominant trait) could have a child who has blue eyes (recessive trait)?

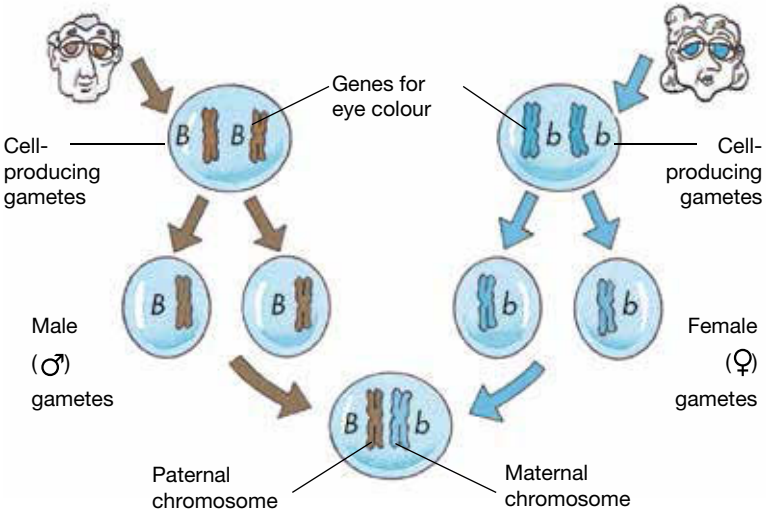

FIGURE 2.77 Alleles on chromosomes inherited from each of your parents contribute to your genotype.

SCIENCE AS A HUMAN ENDEAVOUR: Mendel's memos

Gregor Mendel (1822–1884), an Austrian monk, carried out experiments on pea plants in a monastery garden for 17 years. His work was unknown for about 35 years. When it was discovered in 1900, he became known as the 'father of genetics'. From his experiments, Mendel was able to explain patterns of inheritance of certain characteristics. Why did Mendel use pea plants and not cabbages? Pea plants are easily grown in large numbers and have easily identifiable characteristics that have either/or alternatives. Mendel could control their breeding by taking pollen from a particular pea plant and putting it on the stigma of another. Pea plants can also be self-pollinated.

Mendel crossed a pure-breeding tall plant with a pure-breeding short plant. A plant is classed as pure breeding for a characteristic if it has not shown the alternative characteristic for many generations.

Mendel showed the factor for shortness had not disappeared because when he crossed the tall offspring (called the F_1 generation) with each other, about a quarter of those offspring (called the F_2 generation) were short. He called shortness a recessive factor because it was hidden or masked in the F_1 generation. We now know that Mendel's 'factors' are genes. The alternative forms of the factors are alleles.

Mendel investigated one trait at a time. He bred plants for single characteristics such as height. He worked out that if many pure-breeding tall and short plants were crossed and then the first generation (F_1 generation) was also crossed, the ratio of tall to short plants would be about 3:1. He repeated these experiments many times using the other characteristics of the pea plants and came up with similar ratios. This is called the **monohybrid ratio**.

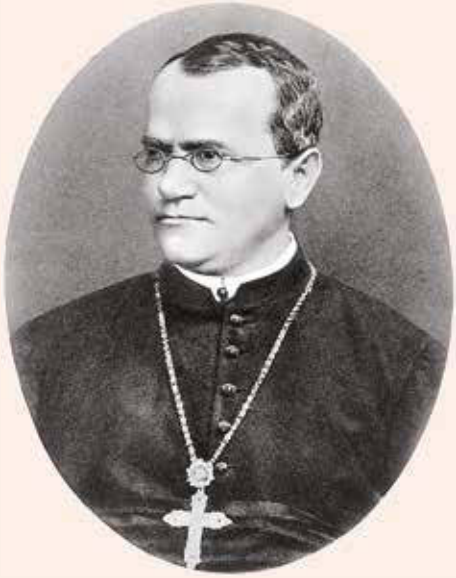

FIGURE 2.78 Gregor Mendel

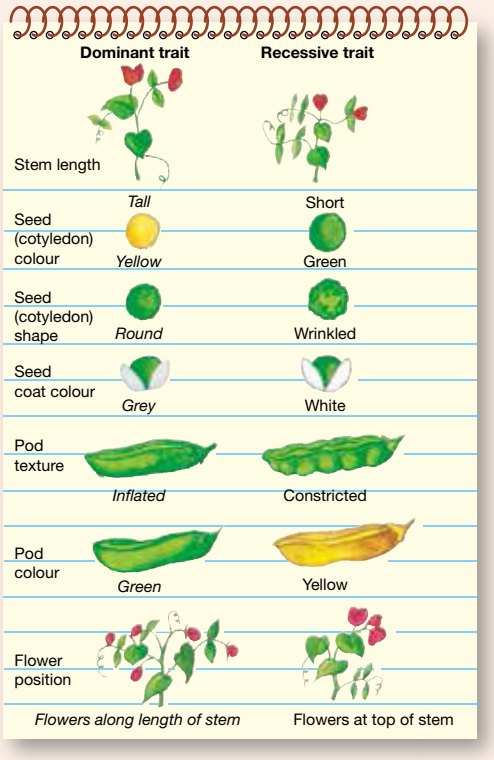

FIGURE 2.79 Pea plants showing the characteristics Mendel used in his experiments

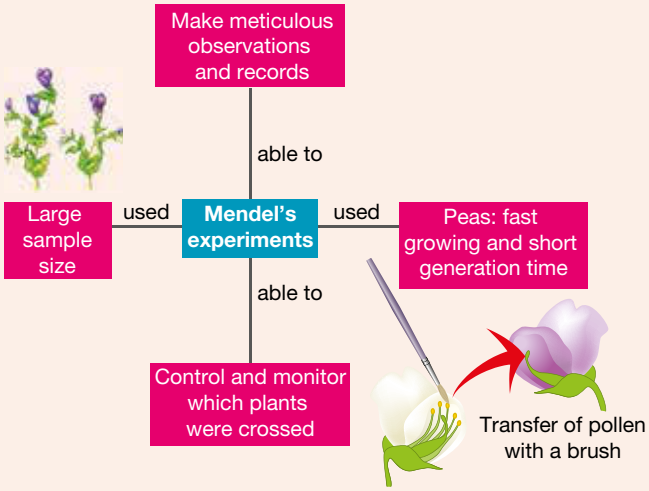

FIGURE 2.80 Mendel's experiments were well designed, and his record-keeping was meticulous.

monohybrid ratio the 3:1 ratio of a particular characteristic for offspring produced by heterozygous parents, controlled by autosomal complete dominant inheritance

EXTENSION: Degrees of dominance

In complete dominance, the expression of one trait is dominant over the other. This results in both the homozygous dominant and heterozygous genotypes being expressed as the same phenotype. In two other types of inheritance, neither allele is dominant over the other.

- In codominance, the heterozygote has the characteristics of both parents. An example of this type of inheritance is seen in the human blood groups.
- In incomplete dominance, the heterozygotes show a phenotype that is intermediate between the phenotypes of the homozygotes. An example of this type of inheritance is seen in the flower colour of snapdragons (seen in figure 2.83).

The phenotype of the heterozygote can indicate the type of inheritance.

You may find variations in the definitions of the terms *recessive*, *dominant*, *codominance* and *incomplete dominance* in various resources. New technologies and new knowledge can modify how we see, understand and communicate our knowledge. This eventually results in the creation, modification or replacement of terminology and theories that are used by a majority or enforced by those with the highest authority or persuasion.

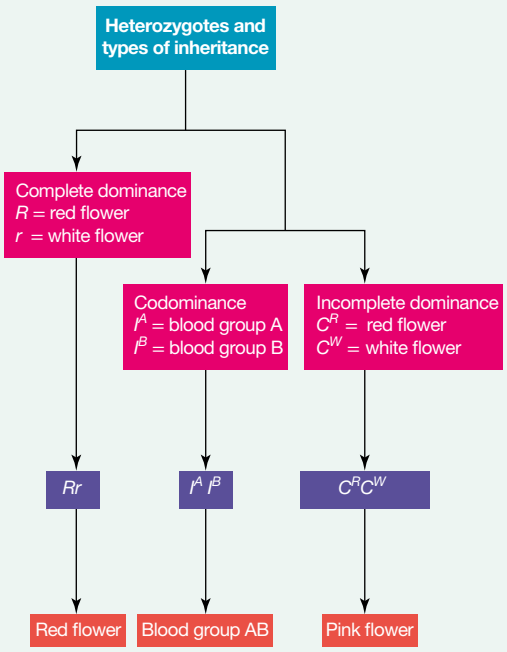

FIGURE 2.81 Different types of dominance

The inheritance of the human ABO blood groups is by codominance. I^A is the allele for blood group A; I^B is the allele for blood group B; *i* is the allele for blood group O. The type of blood group you have determines who you can donate to or receive blood from (as seen in figure 2.82). Which blood type are you? Are you the same blood type as either of your parents?

eles-4224

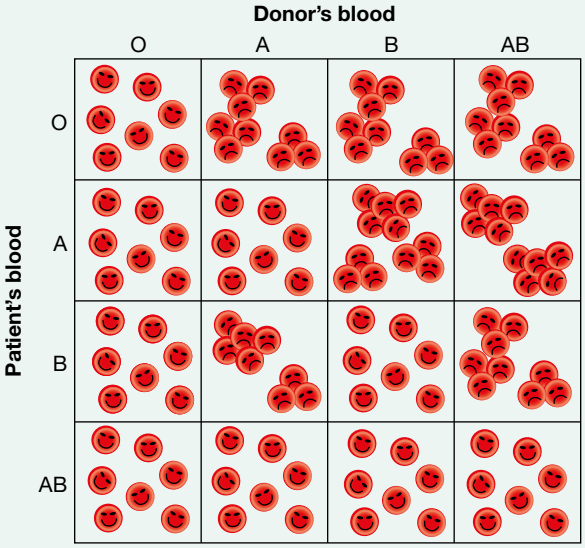

FIGURE 2.82 Blood type needs to be carefully considered when using donated blood.

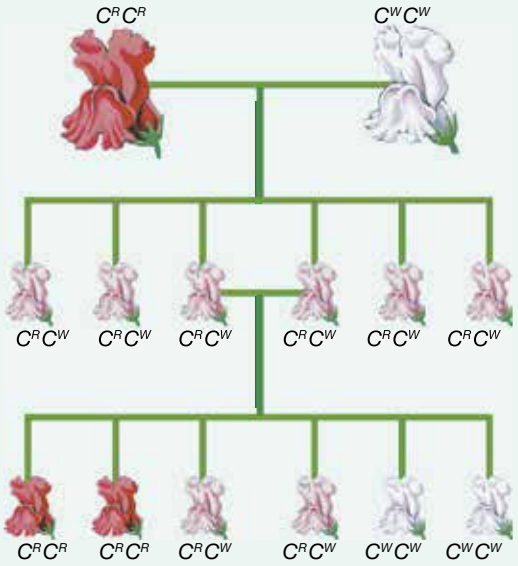

FIGURE 2.83 An example of the inheritance of a trait showing incomplete dominance

Both codominance and incomplete dominance can be considered examples of partial dominance. The common feature of these types of inheritance is that the heterozygote will show or express a phenotype that is different from the phenotype of an individual with either homozygous genotype.

Partial dominance can result in offspring that express a phenotype not observed in either parent.

ACTIVITY: Learning the key terms

On your own, in pairs or in teams, create a rhyme, song or poem that effectively uses as many of the key terms in this subtopic as possible. An example is provided. Add movements or actions for each line and share it with your class.

Alleles are alternative forms of genes
Sometimes showing, sometimes behind the scenes
Genotypes are made up of two of them
Homozygotes have two the same
Heterozygotes have one of each kind
From each parent, alleles you will find.

on Resources

eWorkbooks	Alleles and inheritance (ewbk-5368) Mendel's experiments (ewbk-5370)
Video eLessons	Genotype (eles-4222) Phenotype (eles-4223)
Interactivities	Making families (int-0681) Genotype (int-0668) Generating the phenotype (int-0178)
assesson	Additional automatically marked question sets

2.8 Exercise

learnon

To answer questions online and to receive **immediate feedback** and **sample responses** for every question, go to your learnON title at www.jacplus.com.au.

Select your pathway

LEVEL 1	LEVEL 2	LEVEL 3
Questions 1, 2, 4, 7	Questions 3, 5, 8, 10	Questions 6, 9, 11, 12

Remember and understand

1. State whether the following statements are true or false. Rewrite any false statements to make them true.
   a. When fertilisation takes place, the zygote receives either two maternal chromosomes or two paternal chromosomes in each pair of chromosomes.
   b. A capital letter is used for the allele of the dominant trait (for example, *B*) and a lower-case letter is used for the allele of the recessive trait (for example, *b*).
   c. The recessive trait can only be expressed if the allele for the dominant trait is not present.
   d. The phenotype describes the combination of alleles present whereas the genotype describes the expression of the trait (for example, brown or blue eyes).
   e. People are not usually aware of being a carrier because it does not show in their phenotype, and they may have children who show the trait.
   f. In complete dominance, both the homozygous dominant and heterozygous genotypes express the same phenotype.

2. Match the term with its description in the following table.

Term	Description
a. Fertilisation	A. Characteristics determined by genotype and influenced by environment
b. Gametes	B. Combination of alleles for a particular trait
c. Genetics	C. Sex cells
d. Genotype	D. The branch of science that studies inheritance
e. Inheritance	E. The fusion of male and female gametes
f. Phenotype	F. The passing of characteristics from one generation to the next

3. For each of the following provide a definition and example.
   a. Allele
   b. Gene
   c. Heterozygous genotype
   d. Homozygous dominant genotype
   e. Homozygous recessive genotype
4. A widow's peak is dominant to a straight hairline. Identify the hairline of an individual with the genotype:
   a. *HH* b. *Hh* c. *hh*
5. State how many alleles are on a homologous pair of chromosomes for a particular trait. Provide a reason for your response.
6. Distinguish between the following pairs of terms.
   a. Inheritance and genetics
   b. Genotype and phenotype
   c. Dominant trait and recessive trait
   d. Pure breeding and hybrid

Apply and analyse

7. Mendel obtained a ratio of 3 tall to 1 short plants in the offspring when he crossed pure-breeding tall and short plants. Convert this monohybrid ratio of 3:1 into the following.
   a. A fraction
   b. A percentage
8. A purebred pink flower was bred with a purebred white flower. All the offspring were heterozygous with pink flowers.
   a. Which trait is dominant?
   b. Which trait is recessive?
   c. Write the possible genotypes for plants with pink flowers.
   d. Write the possible genotypes for plants with white flowers.
9. Refer to figure 2.75 with the Davis family tree diagram.
   a. Could the parents of the Davis family, Ken and Margaret, ever have offspring with blue eyes? Explain your answer.
   b. Suggest why not all of Geoff and Linda's children have blue eyes.

Evaluate and create

10. Construct a Venn diagram with the headings 'Determined by genetics' and 'Determined by environmental factors', and then place the following terms in the most appropriate category: eye colour, tattoo, skin colour, cleft chin, freckles, colour blind, hair colour, scar, widow's peak.
11. Investigate two of the following genetic conditions: Huntington's disease, Tay–Sachs, cystic fibrosis, fragile X syndrome or PKU.
    a. Briefly describe each disease.
    b. Is the disease dominant or recessive?
    c. Write the genotype for an individual with the disease.
    d. Based on your findings, do you believe that individuals should find out if they have the allele for the diseases you researched? Justify your response.

12. SIS With reference to information provided regarding Mendel's experiments, answer the following questions.
   a. Suggest why the ability to self-pollinate and cross-pollinate was an advantage for the pea plants in Mendel's experiments.
   b. Suggest four strengths in the design of Mendel's experiments.
   c. Suggest the phenotype of a pea plant that showed the following.
      i. Dominant traits for seed colour, shape and coat colour
      ii. Recessive traits for stem length and flower position
      iii. A dominant trait for pod texture, but a recessive trait for pod colour
   d. Construct a simple table to include the phenotype and genotype for the trait of each plant. Use an appropriate letter to match each of the characteristics Mendel studied.

Fully worked solutions and sample responses are in your digital formats

2.9 Punnett squares and predicting inheritance

LEARNING INTENTION

At the end of this subtopic you will be able to use Punnett squares to predict characteristics of offspring.

2.9.1 Mixing your genes?

Selecting a mate can be one of the most crucial decisions in your life. This selection process involves both conscious and unconscious choices. Next time you look at that special person, take a *really* good look. One day you might be mixing your genes together! What might the result be?

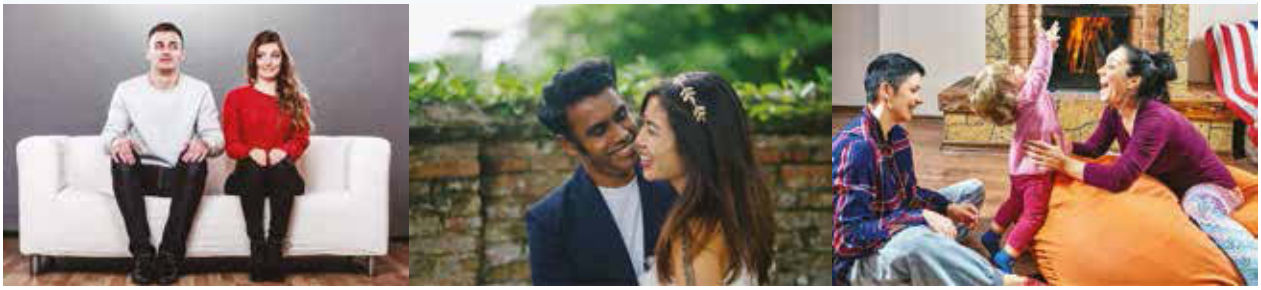

FIGURE 2.84 The genes of parents affects the genes of their offspring.

This is a question that not only faces individuals selecting a mate but those who choose to reproduce through assisted technologies. The combination of genes greatly determines the traits of an offspring.

The chances of having offspring that show a particular trait depends on the trait's type of inheritance; that is, whether it is inherited by complete dominance, codominance, incomplete dominance or **sex-linked inheritance**.

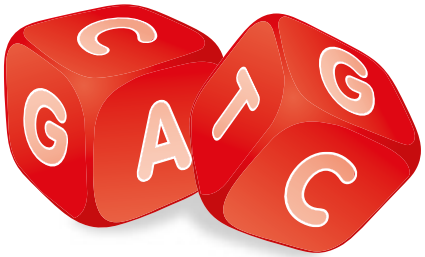

FIGURE 2.85 An element of chance is involved in why you are you!

sex-linked inheritance an inherited trait coded for by genes located on sex chromosomes

2.9.2 Punnett squares: Predicting possibilities

Reginald Punnett (1875–1967) was a geneticist who supported Mendel's ideas. He repeated Mendel's experiments with peas and also did his own genetic experiments on poultry. Punnett is responsible for designing a special type of diagram, which is named after him. A **Punnett square** is a diagram that is used to predict the outcome of a genetic cross for each offspring.

A Punnett square shows which alleles for a particular trait are present in the gametes of each parent. It then shows possible ways in which these can be combined. The alleles in each of the parent's genotypes for that trait are put in the outside squares and then combined together to show the possible genotypes of the offspring.

FIGURE 2.86 In a Punnett square, alleles from each parent's genotype are used to determine the possible genotypes of the offspring.

Punnett square for $Bb \times Bb$

B = allele for brown eyes

b = allele for blue eyes

		Father	
Mother	Possible gametes	B	b
	B	BB	Bb
	b	Bb	bb

Offspring probabilities

Genotype: $\frac{1}{4}BB$: $\frac{1}{2}Bb$: $\frac{1}{4}bb$

Phenotype: $\frac{3}{4}$ brown eyes: $\frac{1}{4}$ blue eyes

Reviewing alleles

Depending on the type of inheritance, the alleles that may be inherited and shown on a Punnett square can be represented in slightly different ways. This was introduced earlier in section 2.8.4. Representing alleles currently is vital for use in Punnett squares. Some examples are shown in table 2.6.

When you are selecting letters to use to represent your alleles, ensure you use letters in which the capital and lower case is easily distinguished (for example, B and b or A and a). If this is not possible, place a line above the allele for the recessive trait to make them easier to distinguish (for example, C and $\bar{c}$ or S and $\bar{s}$). If alleles are on sex chromosomes, the sex chromosome (X or Y) should also be shown.

TABLE 2.6 Representing alleles

Type of inheritance	How to write the alleles	How to write the genotypes
Complete dominance (e.g. dominant/recessive) on an autosome	Use a capital letter for the allele of the dominant trait (e.g. B) and a lower-case version of the same letter for the allele for the recessive trait (e.g. b).	BB, Bb or bb
Incomplete dominance or codominance on autosomes	Different letters are used to represent each allele, and these are written as a superscript on a shared capital letter (e.g. C^R and C^W or I^A and I^B).	I^AI^A, I^AI^B or I^BI^B
Sex-linked (e.g. X-linked inheritance)	If the allele is located on the sex chromosome X, the capital letter X is used with a superscript (e.g. X^B and X^b).	X^BX^B, X^BX^b, X^bX^b, X^BY or X^bY

The examples in section 2.9.3 show examples of Punnett squares with complete dominance. Figures 2.93 and 2.95 in the extension boxes show examples of Punnett squares involving codominance and sex linkage.

Punnett square a diagram used to predict the outcome of a genetic cross

2.9.3 Creating Punnett squares

Remember Linda Swift and Geoff Davis from subtopic 2.8. The inheritance of eye colour was shown in their family. Brown eyes were shown to be dominant to blue eyes. Figure 2.87 shows that Geoff has brown eyes (*Bb*), Linda has blue eyes (*bb*) and their children have either brown or blue eyes.

But how were the alleles from each parent inherited? The mix of alleles that Linda and Geoff contributed to their children's genetic make-up shown in figure 2.88 can be simplified by using a Punnett square.

This example can also be seen in figure 2.89. The Punnett square created tells us that the chance of producing a child with the combination *Bb* (heterozygous) is two out of four or 50 per cent, and the chance of producing the combination *bb* (homozygous recessive) is also two out of four or 50 per cent.

Hence, each of Linda and Geoff's children have a 50 per cent chance of having blue eyes and a 50 per cent chance of having brown eyes (you can also write this as a simplified ratio — 1 brown:1 blue).

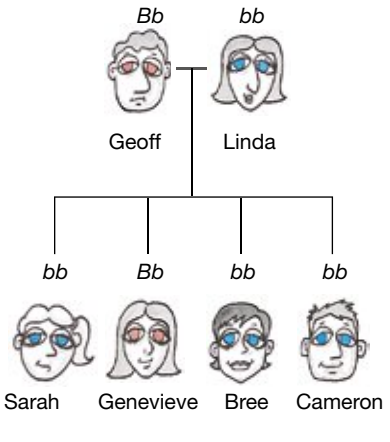

FIGURE 2.87 The inheritance of blue eyes is recessive to the inheritance of brown eyes.

FIGURE 2.88 The chromosomes showing the different alleles of eye colours (*Note:* the entire chromosome has been coloured to show the allele. In reality, the gene for eye colour would only be a very small section of the chromosome.)

	Linda	Geoff	Genevieve	Cameron	Sarah	Bree
Combination of alleles	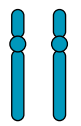	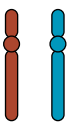	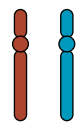	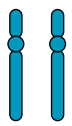	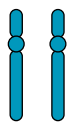	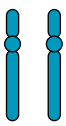
Genotype	*bb*	*Bb*	*Bb*	*bb*	*bb*	*bb*
Phenotype	Blue eyes	Brown eyes	Brown eyes	Blue eyes	Blue eyes	Blue eyes

FIGURE 2.89 Punnett squares show us the chance of offspring inheriting particular combinations.

Punnett square *Bb* × *bb*
B = allele for brown eyes
b = allele for blue eyes

Linda

Geoff Possible gametes	*b*	*b*
B	*Bb*	*bb*
b	*Bb*	*bb*

Offspring probabilities

Genotype: $\frac{1}{2}$ *Bb*: $\frac{1}{2}$ *bb*

Phenotype: $\frac{1}{2}$ brown eyes: $\frac{1}{2}$ blue eyes

To create a Punnett square:

1. Write down the cross that is occurring, showing the genotypes of the two parents.
2. Create a grid that is 3 x 3 squares.
3. Show gametes that are passed on from one parent in the first column (leave the first square blank). So, for example, in figure 2.89, Linda, who is *bb*, will only be able to pass on *b* in their gametes.
4. Show gametes that are passed on from the other parent in the first row (leaving the first square blank). So, in the example in figure 2.89, Geoff, who is *Bb*, will have *B* in half their gametes and *b* in the other half.
5. Fill in the boxes by taking looking at the gamete from the mother and gamete from the father, and combining these to make the genotype (if this leads to a heterozygote, the allele for the dominant trait should be listed first).
6. Use the Punnett square to determine probabilities. These may be expressed as fractions, percentages or ratios.

It is important to note that the chance of inheritance calculated for one child is not dependent on the inheritance of another. As with a coin toss, each is an independent event.

Punnett square between two heterozygous individuals

Let's look at another example of completing a Punnett square, outlined in figure 2.90.

Two parents, Belinda and Paul, decided to have a child. They wish to determine the chance that their child will have unattached earlobes, which is dominant over attached earlobes. Both Belinda and Paul are heterozygous (*Ee*) for this trait.

The ratio of genotypes is 1 *EE* : 2 *Ee* : 1 *ee* (or a 25 per cent chance of *EE*, a 50 per cent chance of *Ee* and a 25 per cent chance of *ee*).

The ratio of phenotypes is 3 unattached earlobes: 1 attached earlobes (or a 75 per cent chance of unattached, and a 25 per cent chance of attached).

FIGURE 2.90 A Punnett square for Belinda and Paul

Punnett square for *Ee* × *Ee*

E = allele for unattached earlobes

e = allele for attached earlobes

		Belinda	
	Possible gametes	*E*	*e*
Paul	*E*	*EE*	*Ee*
	e	*Ee*	*ee*

CASE STUDY: Genetic inheritance and cystic fibrosis

About 1 in 2500 people suffer from an genetic disorder called cystic fibrosis (CF). The CF gene is located on chromosome number 7. Cystic fibrosis is a recessive trait. In the CF allele, one amino acid in a chain of 1480 amino acids is not produced, causing a faulty protein to be synthesised. This results in the production of large amounts of thick mucus by cells lining the lungs and in the pancreas, where digestive juices are secreted. The mucus interferes with the working of the respiratory and digestive systems. Infection readily occurs and sufferers tend to have a shortened life span.

Checking to see if you are a CF carrier

Since the identification of the defective allele in 1989, the DNA of parents-to-be can be analysed to find out if they carry the allele for cystic fibrosis. Around 1 in 25 Australians are thought to be carriers of this allele. This means they could have a child with cystic fibrosis. For example, if both parents are carriers, the chance is 1 in 4 that they will have a child with cystic fibrosis.

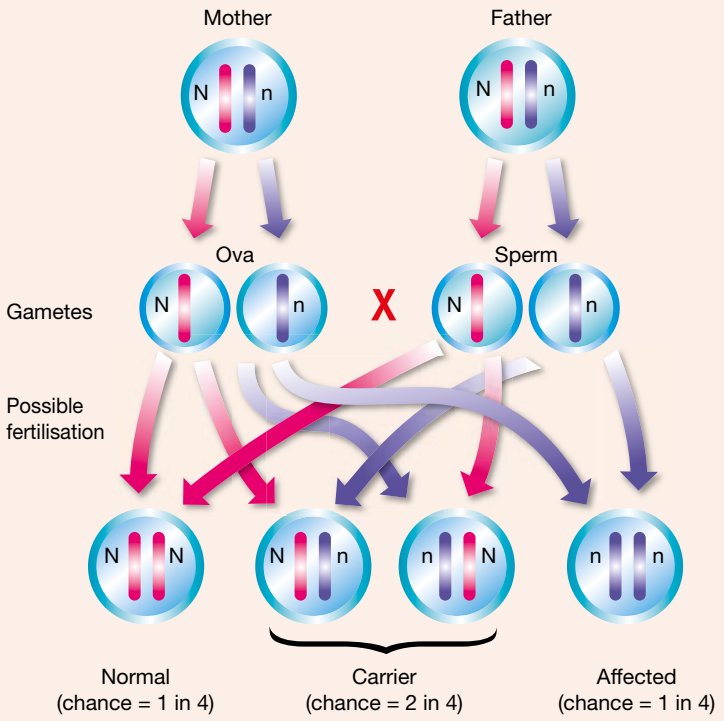

FIGURE 2.91 The likelihood of a child suffering from cystic fibrosis

A chance event?

Genetic counselling can help parents-to-be who are both carriers of the CF allele with their decision about whether to have a child. If they decide to go ahead, genetic tests can be used to determine the genotype of the embryo. If both parents are heterozygous for cystic fibrosis, as shown in figure 2.92, each child has a 25 per cent chance of having cystic fibrosis (through being homozygous recessive), and a 75 per cent chance of not having the disease. It is important to note that the chance is independent for each child. If the parents already had one child with cystic fibrosis, the next child would still have a 25 per cent chance of having it. Additionally, each child has a 50 per cent chance of not having the disorder but being a carrier with one CF allele. You can see how these chances are calculated in the Punnett square shown in figure 2.92.

If the genetic test shows that the child will have cystic fibrosis, the parents need to consider many important factors around this. Genetic counselling may also help the parents with this very difficult decision.

FIGURE 2.92 If these two heterozygous parents had five children, would it be possible for none of them to have the disease?

Punnett square for $Nn \times Nn$

N = normal allele

n = cystic fibrosis allele

	N	n
N	NN	Nn
n	Nn	nn

Offspring probabilities

Genotype: $\frac{1}{4}$ NN: $\frac{1}{2}$ Nn: $\frac{1}{4}$ nn

Phenotype: $\frac{3}{4}$ normal: $\frac{1}{4}$ cystic fibrosis

EXTENSION: Using Punnett squares for incomplete dominance and multiple alleles

Do you know which type of blood you have flowing through your capillaries? The inheritance of your blood type involves multiple alleles, and both codominant inheritance and complete dominance.

The ABO gene — multiple alleles

The inheritance of blood types A, B, AB, and O are determined by the ABO gene. There are three different alleles for the ABO gene. Two of these carry instructions to make a particular type of protein called an antigen; the other does not.

One of the alleles codes for antigen A and the other codes for antigen B. If you possess both alleles, you have the instructions to produce both antigen A and antigen B. This is an example of codominant inheritance because both blood types are expressed in the heterozygote. If you refer to the ABO gene as *I,* the allele that codes for making

- antigen A can be referred to as I^A
- antigen B can be referred to as I^B.

The ability to make antigen A or B is shown as a capital letter because it is dominant to the inability to make either antigen (which is recessive). If you refer to the ABO gene as *I*, then the allele that codes for making neither antigen can be referred to as *i*.

Blood type A, B, AB, or O?

The combination of the ABO alleles in your genotype determines your blood type. If your genotype is *ii*, you will have blood type O. If it is I^Ai, you will have blood type A, and if I^AI^B, you will have blood type AB. Table 2.7 shows the six possible genotypes and the blood groups that they code for.

TABLE 2.7 Genotype and phenotype of blood groups

Genotype	Phenotype
$I^A I^A$	Blood type A
$I^A i$	Blood type A
$I^B I^B$	Blood type B
$I^B i$	Blood type B
$I^A I^B$	Blood type AB
ii	Blood type O

Are my family all the same blood type?

Can you have a blood type different from both of your parents? The answer is yes! As shown in the example in figure 2.93, Mallory (blood type AB) and her husband, Tom (blood type O), decide to have children. A Punnett square can be used to predict the blood types that are possible for their children.

This calculates that each child has a 50 per cent chance of inheriting blood type A or blood type B — blood types that neither parent possesses.

In fact, a parent with blood type AB cannot have a child with type O blood. A parent with type O blood cannot have a child with AB blood. Can you create Punnett squares to show why?

FIGURE 2.93 The inheritance of blood type

Punnett square for $I^A I^B \times ii$
I^A = allele for blood type A
I^B = allele for blood type B
i = allele for blood type O

Possible gametes	I^A	I^B
i	$I^A i$	$I^B i$
i	$I^A i$	$I^B i$

Offspring probabilities

Genotype: $\frac{1}{2} I^A i : \frac{1}{2} I^B i$

Phenotype: $\frac{1}{2}$ blood type A: $\frac{1}{2}$ blood type B

EXTENSION: Using Punnett squares to show sex-linked inheritance

The genes that have been considered so far have been those on autosomes (chromosomes 1 to 22). These types of genes show autosomal inheritance. The genes for some traits, however, are located on sex chromosomes. These traits are referred to as being sex-linked. If they are located on the X chromosome, the type of inheritance is called X-linked. If they are located on the Y chromosome, it is called Y-linked. The small size of the Y chromosome means it does not contain many genes, and most examples of sex-linkage that you will come across will be those of X-linkage.

Inherited gene and chromosome abnormalities may result in genetic disorders. These can be slight, such as red–green colour blindness, or more severe, such as haemophilia, a disorder in which the blood does not clot.

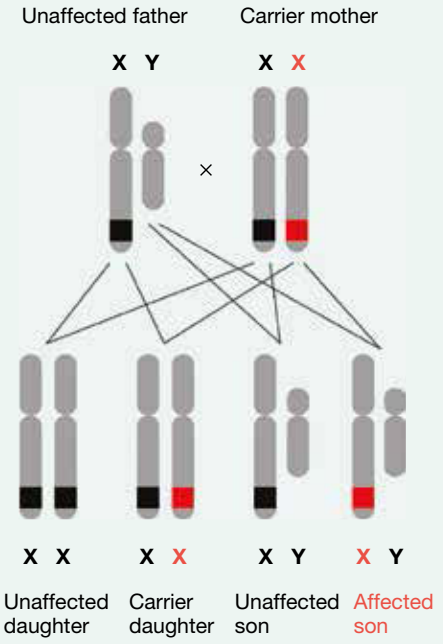

FIGURE 2.94 The inheritance of haemophilia. The allele for haemophilia is shown in red.

The X-files

Haemophilia and some forms of colour blindness are examples of X-linked recessive traits. This means that females need to receive two alleles for the recessive trait, whereas males need to receive only one. This is why males are more likely to show these traits than females.

The genotype for X-linked traits includes the sex chromosomes in its description.

- Females may be heterozygous, X^BX^b, or homozygous, X^bX^b or X^BX^B.
- Males only possess one X chromosome and so one copy of the gene. They are referred to as hemizygous and would have the genotypes X^BY or X^bY.

When stating the phenotypes for X-linked traits it is important to also specify the person's gender (for example, colour blind male).

When writing out the phenotype of an X-linked trait, it is important to also show the gender of the individual.

FIGURE 2.95 The inheritance of an X-linked trait

Punnett square $X^BX^b \times X^bY$
X^B = allele for normal vision
X^b = allele for colour blindness

Possible gametes	X^B	X^b
X^b	X^BX^b	X^bX^b
Y	X^BY	X^bY

Offspring probabilities

Genotype: $\frac{1}{4}$ X^BX^b: $\frac{1}{4}$ X^bX^b: $\frac{1}{4}$ X^BY: $\frac{1}{4}$ X^bY

Phenotype: $\frac{1}{4}$ normal vision female: $\frac{1}{4}$ colour blind female: $\frac{1}{4}$ normal vision male: $\frac{1}{4}$ colour blind male

ACTIVITY: Researching sex-linked conditions

Research two examples of sex-linked conditions (one X-linked and one Y-linked), report on the characteristic features for these conditions and explain their inheritance. Compare this with other individuals in the class.

on Resources

eWorkbook Practising Punnett squares (ewbk-5372)

Interactivity Punnett squares (int-8131)

assesson Additional automatically marked question sets

2.9 Exercise

learnon

To answer questions online and to receive **immediate feedback** and **sample responses** for every question, go to your learnON title at www.jacplus.com.au.

Select your pathway

LEVEL 1	LEVEL 2	LEVEL 3
Questions 1, 2, 3, 4	Questions 6, 7, 9, 11	Questions 5, 8, 10, 12, 13

Remember and understand

1. a. Describe the function of a Punnett square.
   b. Provide an example of a Punnett square.
2. a. State the genotype of the following individuals.
      i. Heterozygous for a widow's peak
      ii. Homozygous for no widow's peak
   b. The two individuals from part (a) have a child. Show this in a Punnett square, and outline the genotypic and phenotypic ratios.

Apply and analyse

3. Predict the probabilities of the phenotypes and genotypes of the offspring of the following, using the provided Punnett squares.
   a. A homozygous brown-eyed parent and a blue-eyed parent
   b. Two parents heterozygous for brown eyes

Punnett square for *BB* × bb
B = allele for brown eyes
b = allele for blue eyes

	B	*B*
b		
b		

Punnett square for *Bb* × *Bb*
B = allele for brown eyes
b = allele for blue eyes

	B	*b*
B		
b		

4. A student completed their Punnett square, but forgot to note down the genotypes and the phenotypes of the parents when examining the earlobe trait. Determine the identity of the parents and enter this into the Punnett square shown.

Punnett square for
A = allele for attached earlobes
a = allele for unattached earlobes

	Aa	*aa*
	Aa	*aa*

Offspring probabilities
Genotype: 2 Aa: 2 aa
Phenotype: 2 attached
2 unattached

5. A majority of traits are inherited on autosomes. Some traits are inherited on the sex chromosomes. For an X-linked recessive trait to be expressed, the allele for the dominant trait cannot be present. Suggest why males have a greater chance of showing an X-linked recessive trait than females.
6. Two individuals are carriers for cystic fibrosis, a recessive trait that leads to issues with a membrane protein. They are planning to have a child.
   a. What is the chance that their child will have cystic fibrosis?
   b. The two individuals have a baby daughter. At birth, screening shows that she does not have cystic fibrosis. What is the chance this child is a carrier for cystic fibrosis?
7. An scientist crosses a two homozygous plants — one with yellow peas and one with green peas. All 150 resulting offspring are yellow.
   a. What trait is dominant? How do you know?
   b. What are the genotypes of the parents and the offspring?
   c. Show this cross using a Punnett square.

   The offspring are allowed to interbreed. Of the 800 offspring produced, 589 are yellow and 211 are green.
   d. Show this in a Punnett square.
   e. Does the Punnett square account for the results? Account for any differences.
   f. Why is this known as a monohybrid cross?
8. In blood type, A type blood is dominant to O type blood. B type blood is also dominant to O type blood. The alleles for each are represented as I^A (for A type), I^B (for B type) and *i* (for O type).
   a. A mother who is homozygous for A type blood has a child with a father who has O type blood. Using a Punnett square, show the likelihood for the different blood types in her child.
   b. When an individual has both the I^A and I^B alleles, they have AB blood (as neither A or B are dominant over each other; this is known as co-dominance). Construct a Punnett square showing the probabilities of the different blood types if two AB parents have a child.
   c. Determine the chance of a couple with blood types AB and A having a child with the following.
      i. Blood type A
      ii. Blood type B
      iii. Blood type AB
      iv. Blood type O
   d. Can a father with blood type A and a mother with blood type B have a child with blood type O? Explain.

9. Construct Punnett squares and use the provided table to assist you in answering the following questions.

TABLE Examples of dominant and recessive traits

Dominant trait	Recessive trait
Unattached earlobes	Attached earlobes
Mid-digital hair present	Mid-digital hair absent
Normal skin pigmentation	Pigmentation lacking (albinism)
Non-red hair	Red hair
Rhesus-positive (Rh +ve) blood	Rhesus-negative (Rh –ve) blood
Dwarf stature (achondroplasia)	Average stature
Widow's peak	Straight hairline

a. Find the probability of Sally (who is homozygous for dwarf stature) and Tom (who has average stature) having a child with dwarf stature.
b. Find the probability of Fred (who is heterozygous for dwarf stature) and Susy (who has average stature) having a child with dwarf stature.
c. What is the chance of two parents who are both heterozygous for free earlobes having a child with attached ear lobes?
d. Michael is heterozygous for mid-digital hair, whereas Debbie does not have mid-digital hair. What is the chance of their children having mid-digital hair?

Evaluate and create

10. SIS Some experts suggest that the major histocompatibility complex can influence mate selection. Research this claim and discuss your findings.
11. a. What is sexual selection? Give two examples.
    b. How is sexual selection different from natural selection?
    c. Suggest implications of sexual selection for our species. (You should describe inheritance in your response.)
    d. Suggest the possible impact of sexual selection on your future reproductive life.
12. While the science of love is still in its infancy, advances in molecular biology and technology have increasingly allowed us to peer through its window.
    a. Find out examples of research on the chemistry of love or love potions.
    b. Do you believe that this research should be continued? Justify your response.
    c. Suggest possible issues that may arise with the knowledge obtained and its possible applications.
    d. Discuss if, how and who should regulate or control this type of research.
13.

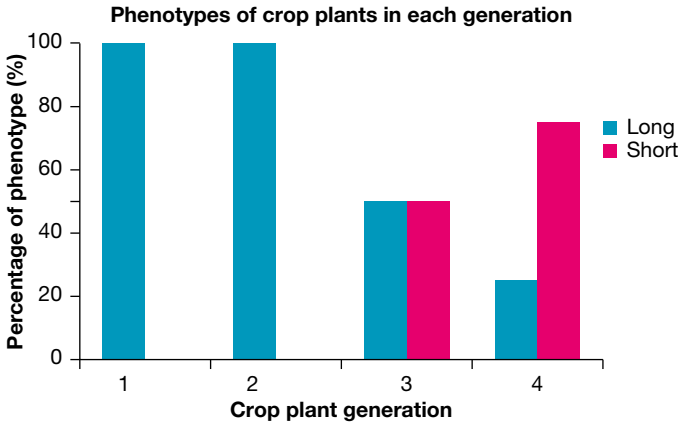

SIS A farmer is tracking the size of his crops over generations. He knows that tall crops are dominant to short crops. Each generation he crosses the plants to a short crop, and observes the phenotypes in the successive generation. The results of the crosses are shown in the following graph.
    a. Discuss the trends seen in this graph.
    b. Why does the short crop trait only appear for the first time in offspring in the third generation? Justify your response.
    c. The farmer decides he only wants tall plants. What genotype plant does he need to breed from the short plant crop he has in order to allow for this?
    d. What would you expect to see in the fifth generation? Show this using Punnett squares.

Fully worked solutions and sample responses are available in your digital formats.

2.10 Interpreting pedigree charts

LEARNING INTENTION

At the end of this subtopic you will be able to interpret pedigree charts and describe patterns of inheritance shown within them.

2.10.1 What are pedigree charts?

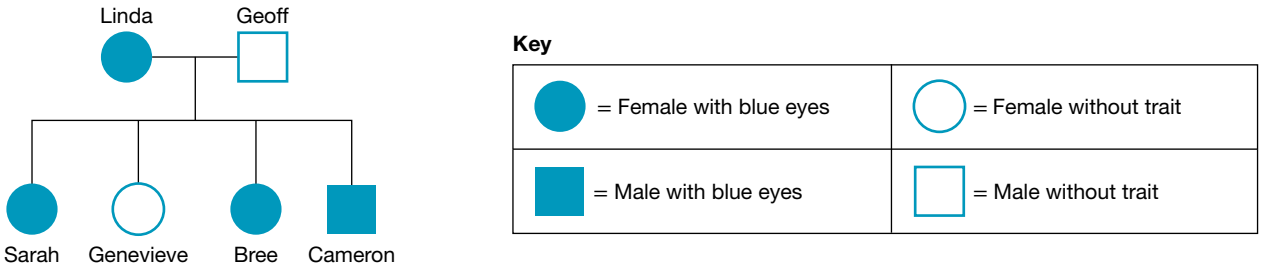

FIGURE 2.96 An example of a pedigree chart

A diagram that shows a family's relationships and how characteristics are passed on from one generation to the next is a **pedigree chart**. A pedigree chart for Linda and Geoff's family is shown in figure 2.96.

pedigree chart diagram showing the family tree and a particular inherited characteristic for family members

Some rules for drawing pedigree charts are outlined in figure 2.97.

FIGURE 2.97 Different symbols represent different aspects of a pedigree

1. To show the gender of an individual:

a square is used to represent a male

a circle is used to represent a female.

2. To show which individuals show a particular trait, an individual's symbol is shaded and this information is shown in a key next to the pedigree chart.

Female with trait

Male with trait

Female without trait

Male without trait

3. To show carriers of traits, the symbol may have a dot or be half shaded

Female carrier

Male carrier

It is important to note, however, that carriers' symbols are not always dotted and may appear blank.

4. To show the marriage or breeding relationship between individuals:

a line connecting the male and female is used to represent a breeding couple or marriage.

Breeding relationship resulting in an only child (in this case, a daughter)

5. To show the offspring relationships:

a line from the breeding couple/marriage line indicates children.

Breeding relationship resulting in two children (in this case, a daughter and son)

2.10.2 Who's who in a pedigree chart?

Pedigree charts can be used to observe patterns and predict the inheritance of traits within families. Patterns in the inheritance of these traits can also show whether the trait is dominant or recessive and whether it is carried on an autosome or sex chromosome.

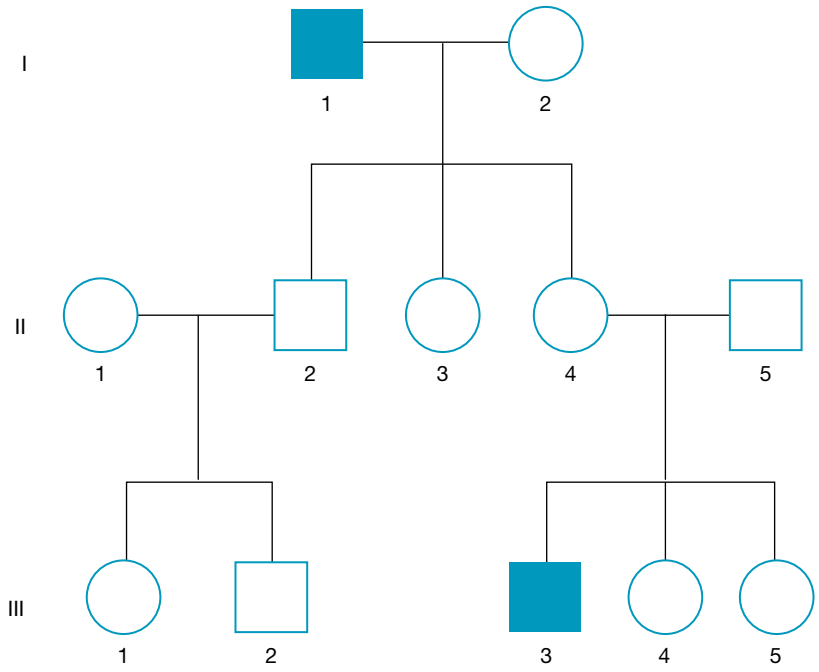

FIGURE 2.98 Each individual is numbered and each generation labelled in a pedigree chart

The pedigree chart in figure 2.98 shows how individuals and generations can be identified so interpretation of patterns can be more effectively communicated. The shaded individual at the top of the chart is identified as I-1 (individual 1 in the first generation) and the shaded individual in the bottom row is identified as III-3 (individual 3 in the third generation). The daughters of individual I-1 are identified as II-1, II-3 and II-4.

2.10.3 Naming inheritance

The inheritance of various traits can be described in terms of the location of the gene responsible and whether the inheritance is dominant or recessive. For traits located on the sex chromosomes (X or Y), the trait is considered to be sex-linked. For traits located on the autosomes (1 to 22 in humans), the trait is considered to be autosomal.

Some different types of inheritance are:

- autosomal recessive
- autosomal dominant
- X-linked recessive
- X-linked dominant
- Y-linked.

Pedigrees are a useful way to help determine how a trait may be inherited.

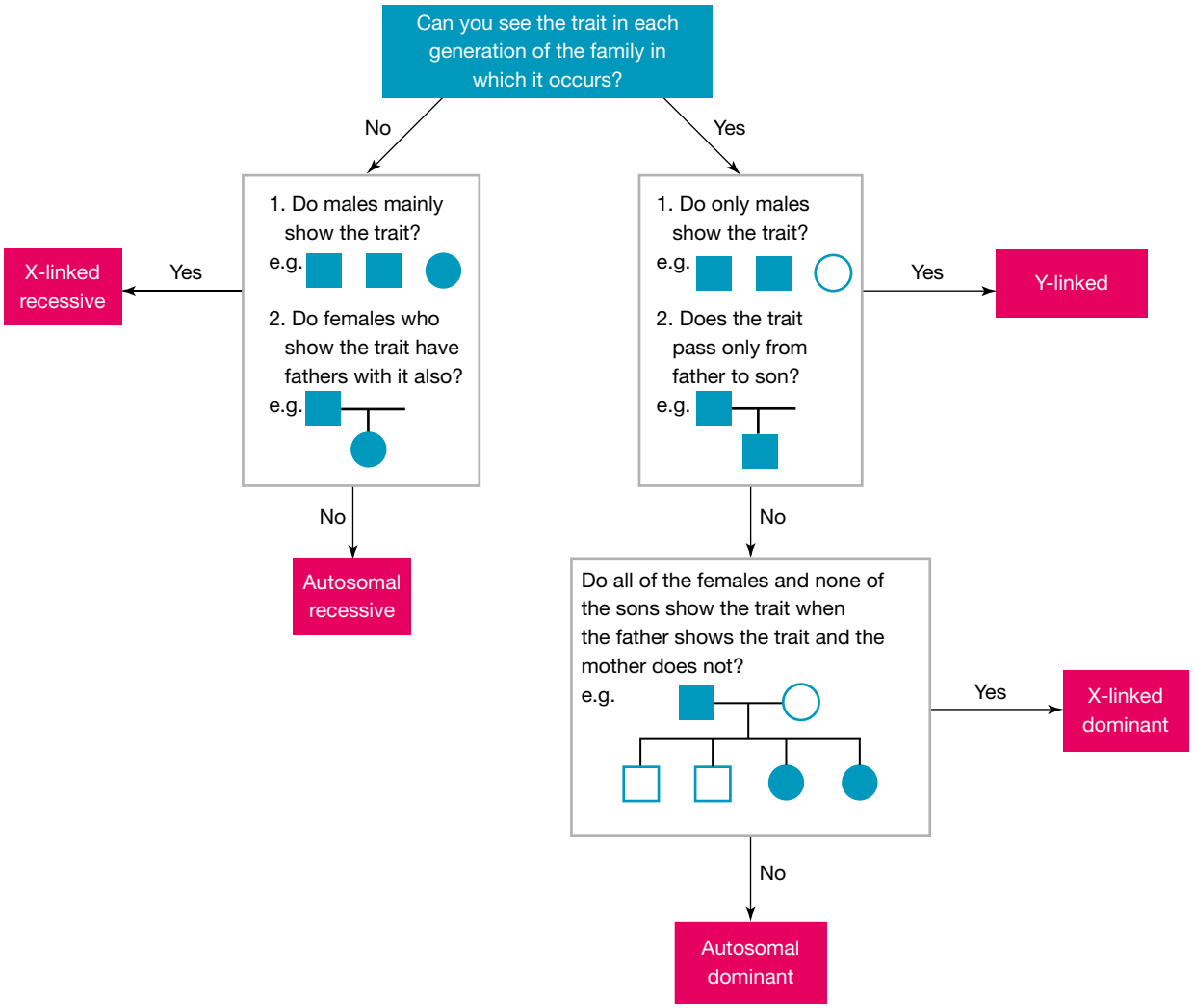

FIGURE 2.99 Determining type of inheritance from a pedigree

Some patterns in pedigrees include the following.

- Dominant traits cannot 'skip' generations — in order to have a dominant trait, at least one parent of an affected individual must also have it (unless it is a new mutation). The trait can be seen in each generation. Once it vanishes from a family, it does not suddenly reappear.
- Recessive traits can 'skip' generations; that is, a child can show the trait without either parents having it.
- Autosomal traits do not usually show an obvious gender skew.
- Sex-linked traits often have a gender skew.

2.10.4 What can be inherited?

Many traits are inherited in various ways, whether this be sex-linked, autosomal, recessive or dominant. This is also the case with many genetic diseases and disorders.

TABLE 2.8 Some diseases that can be inherited

Inherited disorder	Type of inheritance	Symptoms of disorder
Duchenne muscular dystrophy	X-linked recessive	Inability to walk from a young age due to the lack of a functional protein dystrophin, which is vital for muscle function
Haemophilia A and B (HEMA, HEMB)	X-linked recessive	Bleeding disorders
Fragile X syndrome	X-linked dominant	Intellectual disabilities and lower than average IQ
Alport syndrome	X-linked dominant	Kidney disease and hearing loss
Huntington's disease (HD)	Autosomal dominant	Usually mid-life onset; progressive, lethal degenerative neurological disease
Intestinal polyposis	Autosomal dominant	Many small bulges in the colon form; may lead to colon cancer

(continued)

TABLE 2.8 Some diseases that can be inherited (*continued*)

Inherited disorder	Type of inheritance	Symptoms of disorder
Dwarfism	Autosomal dominant	Inhibited growth
Sickle-cell disease	Autosomal recessive	Red blood cells become deformed into a sickle shape when oxygen levels are low, which can lead to impaired mental function, paralysis and organ damage
Thalassaemia (THAL)	Autosomal recessive	Reduced red blood cell levels
Cystic fibrosis	Autosomal recessive	Very thick mucus and phlegm produced in lungs and pancreas, leading to respiratory issues and blockage of many traits

ACTIVITY: Researching genetic disorders

a. In a group, make a list of human genetic disorders. Each person in the group is to write a report on one. Your report could take the form of a poster or brochure.
b. Include which gene or chromosomal abnormality is responsible for the disorder and some of the characteristics the affected person would show.
c. Find out whether organisations are available to support people who have the disorder and their families.

The regulation and timing of when genes are switched on and off is important in the onset of certain genetic diseases. Many genes, such as those controlling the production of enzymes necessary for respiration, are active throughout the life span of a person. Some are switched on only at particular times and in specific tissues. This regulates development. Late onset genetic disorders, such as Huntington's disease and a form of Alzheimer's disease, result from particular defective genes becoming activated later in life. Duchenne muscular dystrophy or muscle deterioration is a disease that gradually develops from late childhood.

The inheritance of different traits

Figures 2.100 to 2.103 show four pedigrees for four different inherited traits.

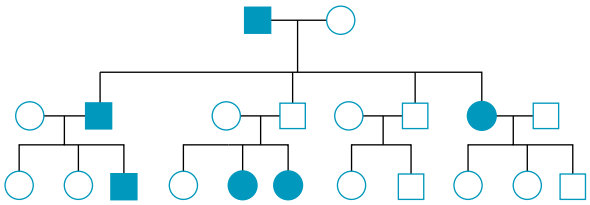

FIGURE 2.100 Pedigree for cystic fibrosis: autosomal recessive. It is able to skip generations, and does not have a gender skew.

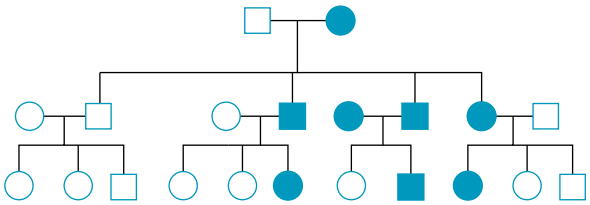

FIGURE 2.101 Pedigree for Huntington's disease: autosomal dominant. It does not skip generations, and does not have a gender skew.

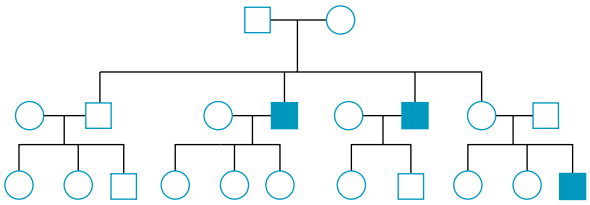

FIGURE 2.102 Pedigree for Duchenne muscular dystrophy: X-linked recessive. It is able to skip generations, and shows an obvious gender skew.

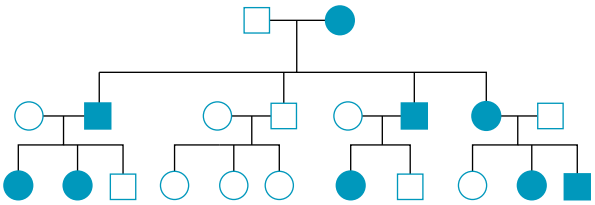

FIGURE 2.103 Pedigree for Fragile X: X-linked dominant. It does not skip generations, and shows an obvious gender skew.

Using pedigrees to determine genotypes

When you determine the type of inheritance from a pedigree, you can determine the genotypes of each individual. If a genotype is unknown (that is, you do not have evidence if they are homozygous or heterozygous), a dash can be used (*A*– means an individual may be *AA* or *Aa*). Often, you can determine the genotype of an unknown individual by looking at their parents or offspring — see table 2.9. (For table 2.9, assume *A* is the allele for the dominant trait and *a* is the allele for is the recessive trait.)

TABLE 2.9 Determining the genotype of an unknown individual

	Affected female	Affected male	Unaffected female	Unaffected male
Autosomal recessive	*aa*	*aa*	*AA* or *Aa*	*AA* or *Aa*
Autosomal dominant	*AA* or *Aa*	*AA* or *Aa*	*aa*	*aa*
X-linked recessive	X^aX^a	X^aY	X^AX^A or X^AX^a	X^AY
X-linked dominant	X^AX^A or X^AX^a	X^AY	X^aX^a	X^aY

Note: you should be confidently able to determine genotypes in autosomal traits. X-linked traits are extension for Year 10.

on Resources

eWorkbook Pedigrees (ewbk-5327)

Video eLesson Autosomal recessive disorders (eles-4221)

Interactivity Pedigrees and genotypes (int-8122)

assesson Additional automatically marked question sets

2.10 Exercise

learnon

To answer questions online and to receive **immediate feedback** and **sample responses** for every question, go to your learnON title at www.jacplus.com.au.

Select your pathway

LEVEL 1	LEVEL 2	LEVEL 3
Questions	Questions	Questions
1, 2, 4, 11	3, 5, 7, 8	6, 9, 10, 12, 13

Remember and understand

1. State whether the following statements are true or false. Rewrite any false statements to make them true.
   a. If someone's sperm or ovum carries a DNA abnormality, their child will be affected.
   b. Haemophilia is an X-linked recessive disease. A female may carry the haemophilia allele without knowing it.
   c. If a male has the haemophilia allele, he can only pass it to his sons.
   d. Circles in pedigree charts represent males.
   e. Pedigree charts can be used to observe patterns and to predict the inheritance of traits within families.
   f. Patterns in the inheritance of traits in pedigree charts can show whether the trait is dominant or recessive, but not whether it is carried on an autosome or sex chromosome.
2. Match the inherited disorder with its type of inheritance in the following table.

Inherited disorder	Type of inheritance
a. Cystic fibrosis	A. Autosomal dominant
b. Haemophilia A	B. Autosomal recessive
c. Huntington's disease	C. X-linked recessive

3. a. Outline two uses of pedigree charts.
   b. Outline how you could describe the identity of individuals with the following notation in a pedigree chart.
      i. I-1 ii. III-3 iii. II-4
4. State the key difference between autosomal inheritance and sex-linked inheritance.
5. **MC** An individual observes a pedigree for a specific trait. They observe that both males and females were affected equally and the trait skipped generations. What is this trait most likely to be?
   A. Autosomal dominant
   B. Autosomal recessive
   C. X-linked dominant
   D. X-linked recessive

Apply and analyse

6.

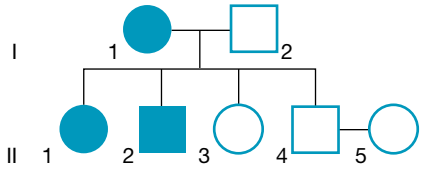

Huntington's disease is an autosomal dominant condition. Refer to the pedigree provided to answer the following questions.
   a. If *H* = Huntington's disease and *h* = normal, state the genotype(s) and phenotypes of the following.
      i. I-1 ii. I-2 iii. II-1
      iv. II-4 v. II-5 vi. II-3
   b. Use a Punnett square to predict the chances of the following.
      i. I-1 and I-2 having a child with Huntington's disease
      ii. II-4 and II-5 having a child with Huntington's disease

Huntington's pedigree

7.

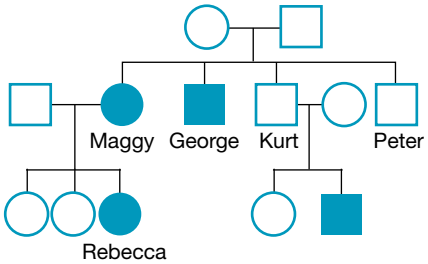

Refer to the pedigree of the family in the following diagram. The inheritance of broad lips (*B*; unshaded individuals) is dominant to the inheritance of thin lips (*b*; shaded individuals).
   a. How many females are shown in the pedigree chart?
   b. How many males are shown in the pedigree chart?
   c. How many females have the thin lips trait?
   d. Suggest the genotype of Maggy's parents.
   e. Suggest how Maggy inherited thin lips when her parents did not.
   f. Suggest the genotypes of (i) Peter, (ii) Kurt, (iii) George and (iv) Rebecca.

Pedigree of lip shape

8.

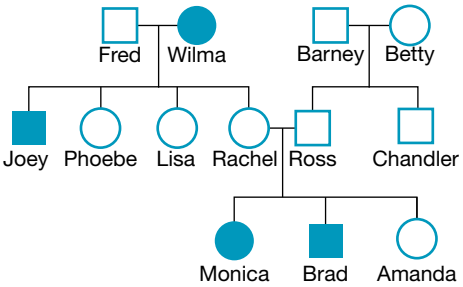

The pedigree provided traces the recessive trait of albinism in a family. The shaded individuals lack pigmentation and are described as being albino.
   a. List any observations from the pedigree that support albinism being a recessive trait.
   b. If the albinism allele was represented as *n* and normal skin pigmentation as *N*, state the possible genotypes for each of the individuals in the pedigree.
   c. Is this trait sex-linked or autosomal? Explain your response.
   d. If Rachel and Ross choose to have another child, what is the chance that this child is albino?

Albinism pedigree

9.

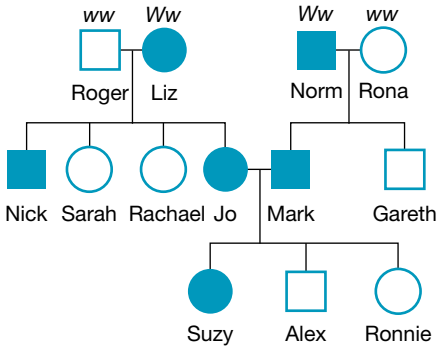

The pedigree provided traces the dominant trait, a widow's peak, in a family.
   a. List any observations from the pedigree that support the widow's peak being a dominant trait.
   b. If the widow's peak allele is represented as *W* and the straight hairline as *w*, state the possible genotypes for each of the individuals in the pedigree.
   c. If Jo and Mark were to have another child, what is the chance of it having a widow's peak?
   d. If Ronnie were to have a child with a man who did not have a widow's peak, what is the probability that their child would have a widow's peak?
   e. If Norm and Rona were to have another child, what is the probability that they would have a child without a widow's peak?

Widow's peak pedigree

10.

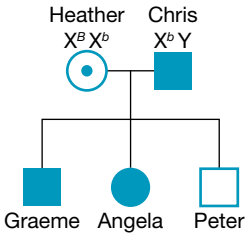

Being colour blind is an X-linked recessive trait. Refer to Chris and Heather's family pedigree chart and information on their inheritance of colour blindness in the following figure.
   a. State the genotype for:
      i. Chris ii. Heather.
   b. State the phenotype for:
      i. Chris ii. Heather.
   c. Is it possible for Peter to have a child who is colour blind? Explain.

Colour-blind pedigree

Evaluate and create

11. A couple, Doris and Joseph, have a daughter, Vicki, and two sons, Joey and Robert. Joey and Robert do not have children, but Vicki has two daughters, Belinda and Alanna. Belinda is married to Paul and has two children, a girl, Allira, and a boy, Hunter. Vicki is married to Chris. Chris's parents are Doreen and Brian. Chris has five brothers and one sister. His sister, Maree, is married to Wayne, and has four children: three boys, David, Daniel and Johnno, and a daughter, Cassie.
   The following individuals have blue eyes: Joseph, Joey, Belinda, Paul, Hunter, Allira, Wayne, David, Johnno and Cassie.
   Show this family as a pedigree and shade all those with blue eyes.
12. Jacob has hypertrichosis or werewolf syndrome, as does his mother. His father, however, does not. Hypertrichosis is an X-linked dominant trait that is characterised by increased hair growth on the face and upper body. Jacob is shown in the following pedigree chart as individual II-4.

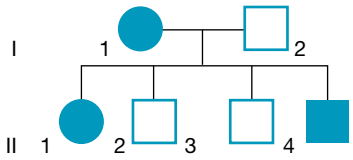

   For the following questions, assume that X^H = hypertrichosis and X^h = normal hair growth.
   a. Use the Punnett square provided to determine the chances of Jacob's parents having children with the syndrome and state the chance of their having the following.
      i. A daughter with hypertrichosis
      ii. A son with hypertrichosis
      iii. A child with hypertrichosis
   b. If Jacob had children with Bella (who does not have hypertrichosis), use a Punnett square to determine the chances of their child being the following.
      i. A daughter who has hypertrichosis
      ii. A son who has hypertrichosis
      iii. A daughter who does not have hypertrichosis
      iv. A son who does not have hypertrichosis
   c. Since Jacob is affected with hypertrichosis, do his sons and daughters have the same chance of inheriting the condition? Explain.
   d. How does this compare to a father who has an autosomal recessive trait? If he shows the trait and his wife does not, what are the chances that his daughters will show the trait? Explain.
   e. How does this compare to a father who has an autosomal dominant trait? If he shows the trait and his wife does not, what are the chances that his daughters will show the trait? Explain.

Hypertrichosis pedigree

	X^H	X^h
X^h	$X^H X^h$	$X^h X^h$
Y	X^H Y	X^h Y

13.

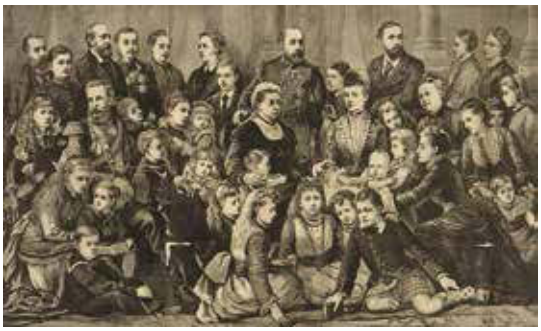

Queen Victoria was a carrier of the X-linked recessive trait haemophilia. This trait affects blood clotting. Queen Victoria carried the allele for haemophilia on one of her X chromosomes. This germline mutation was passed on to other members in her family. Use the pedigree provided to answer the following.
   a. What evidence is there from the pedigree that this trait is X-linked recessive?
   b. If X^H = normal trait and X^h = haemophilia, state the genotype of:
      i. Queen Victoria
      ii. her husband
      iii. her daughter Beatrice
      iv. her son Leopold (Duke of Albany)
      v. her granddaughter Alexandra
      vi. her great grandson Alexei.

c. If Queen Victoria and her husband had had another child, what was the chance of the following?
   i. The child having haemophilia
   ii. The child being a carrier for haemophilia
d. If Alexandra and her husband, Tsar Nikolas II of Russia, had had another child, would they have had the same chance of having a haemophilic son as her mother and father? Explain.
e.

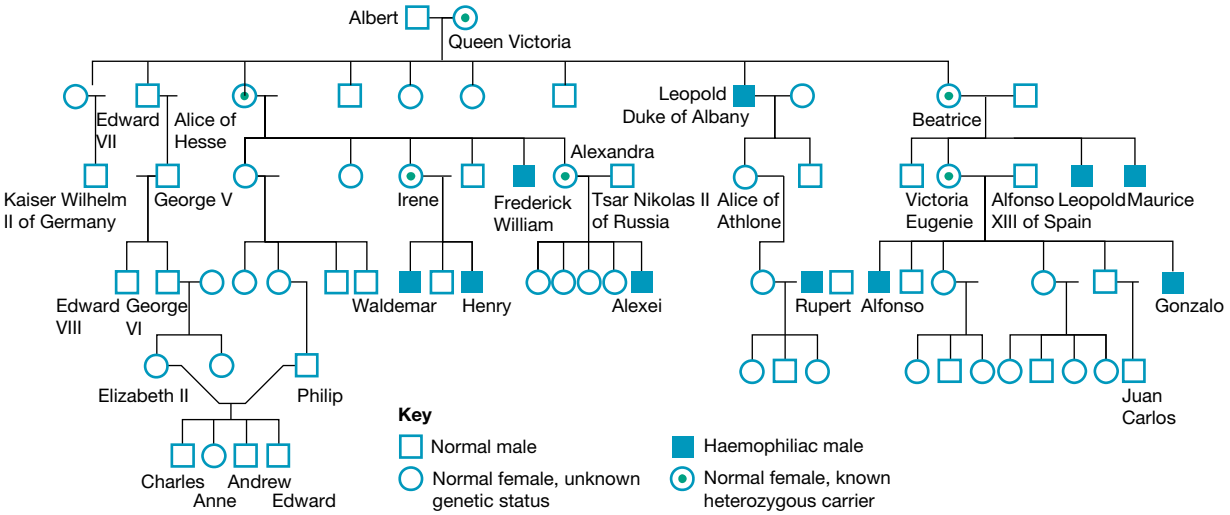

Suggest why our current Queen Elizabeth doesn't have haemophilia and why none of her children are haemophiliacs.

Fully worked solutions and sample responses are available on your digital formats.

2.11 Exposing your genes through genetic testing

LEARNING INTENTION

At the end of this subtopic you will be able to provide examples of several types of genetic tests, suggest reasons for using them, and outline issues relating to their use.

2.11.

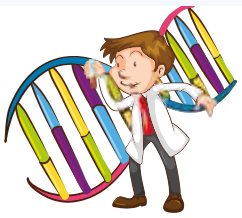

FIGURE 2.104 Usually, you don't know exactly what you are carrying in your genes

1 Do you know what you are carrying?

How much do you want to know about your genes? How much do you need to know about the genes of a potential partner or members of your own family? How can information within your genes for used for you — and against you? Who should have access to your genetic information, and what should they be allowed to do with it?

What are genetic tests? Can you fail them? How can you find out if you have genetic variations that can predispose you and future generations to genetic disorders? If you do, so what?

2.11.2 Genetic tests

A variety of tests can be used to find out the genetic information within your cells. These tests may involve the direct examination of your DNA, microscopic examination of stained chromosomes, or biochemical tests to determine the presence or absence of specific proteins.

Genetic tests can be used to help identify specific genetic variations within your DNA that may relate to your genetic family relationships or to your health. As well as being used to determine gender, genetic tests can be used for the diagnosis, prediction or predisposition to particular genetic diseases or other inherited traits.

Genetic tests may be performed prenatally (before birth), or on newborns, children or adults. Depending on their focus, different types of genetic tests are used. For example, some of these tests focus on predicting the *likelihood* of possessing or passing on a particular inherited disorder, while others focus on whether you actually possess the genetic variation.

Carrier testing

Are you or your partner (or future partner) a carrier of an allele for a recessive trait?

We are all carriers of one or more recessive genetic disorders. Often, the trait will never appear in future generations, because it relies on two parents being carriers for the same disorder. For some of these disorders, however, knowledge of a family history can lead to recommendation for carrier testing. This test can determine the presence of the allele for a recessive trait.

For example, cystic fibrosis (CF) is an example of an autosomal recessive disorder. If you were heterozygous for CF, you would not show the condition — but you would carry the CF allele, and could pass it on to your children. If a couple were both heterozygous for CF, they would each carry a copy of the CF allele. As a consequence, the chance of *each* child inheriting two CF alleles and hence having CF would be 25 per cent. Individuals with family histories of cystic fibrosis often undergo carrier testing.

While carrier testing may not change the couple's plans regarding the conception of their children, it may arm them with knowledge that may result in beneficial management after their arrival.

Preimplantation testing

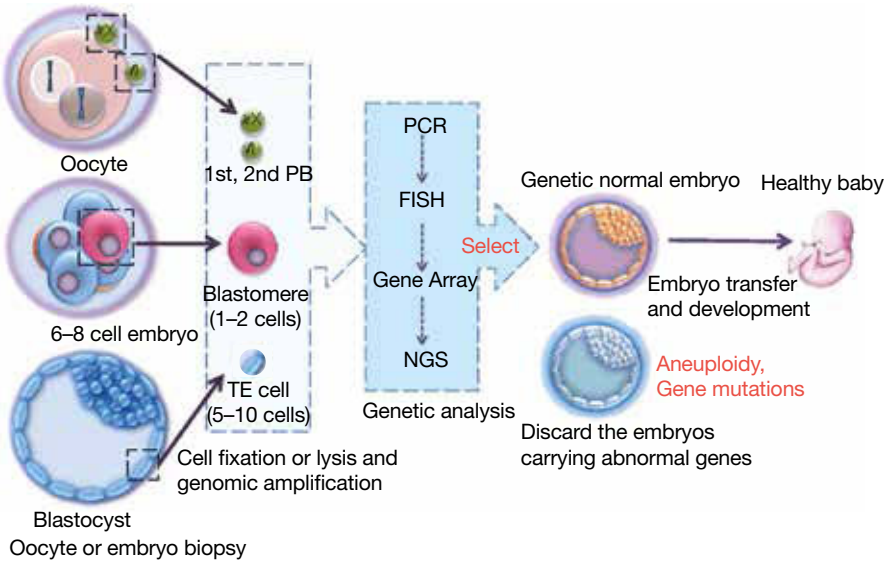

FIGURE 2.105 Preimplantation genetic diagnosis process

Can in vitro fertilisation (IVF) embryos be screened for genetic abnormalities before they are implanted?

Increased use of IVF and assisted reproductive technologies has resulted in the development of other related reproductive technologies. Embryos created using assisted reproduction may be tested for a variety of specific genetic disorders prior to their implantation into the uterus. This testing is particularly useful when concerns about the mother's age are present, meaning the chance of chromosomal abnormalities is increased, or where there is a family history of a particular genetic disorder. As such, the most viable embryos can be selected with an increased chance of survival.

Prenatal screening

Can tests be done to detect abnormalities of a baby when the mother is still pregnant?

Prenatal screening tests can be performed to detect abnormalities in the fetus during pregnancy. These include biochemical tests and analysis of the number and structure of chromosomes. Depending on the stage of development, different procedures are used to collect fetal cells for analysis.

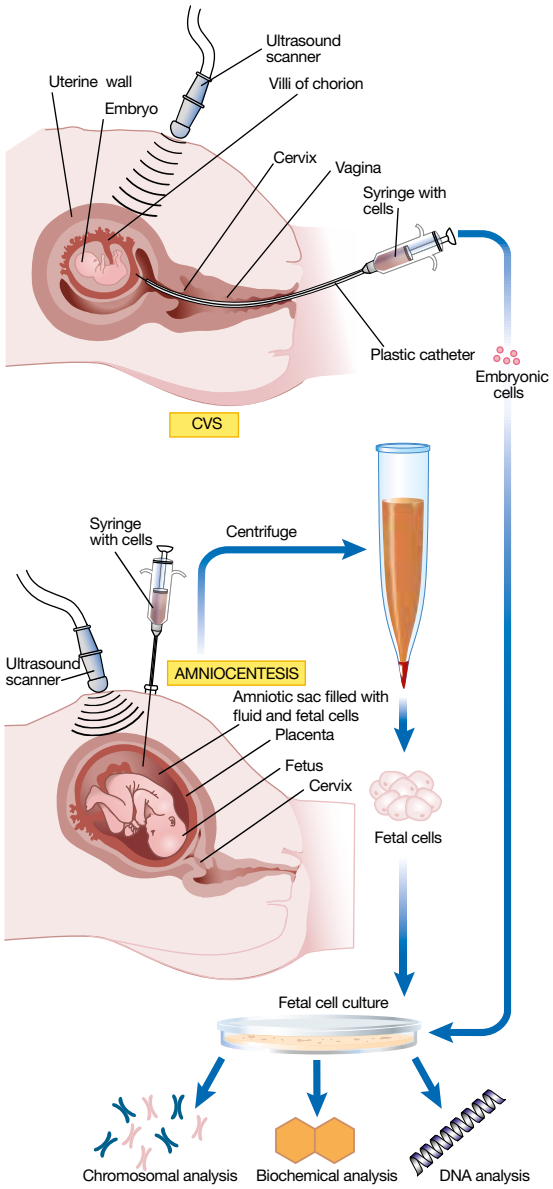

FIGURE 2.106 Chorionic villus sampling (CVS) and amniocentesis are two processes in prenatal screening.

Chorionic villus sampling (CVS) (as shown in figure 2.106) is a procedure in which genetic information about the embryonic cells may be obtained. Usually performed around six to eight weeks of pregnancy, CVS involves removal of tissue from the chorion (a membrane surrounding the fetus which is genetically identical to the embryo).

Another procedure, called **amniocentesis** (also shown in figure 2.106), is used to collect a sample of the amniotic fluid surrounding the fetus. Usually performed around 16 to 18 weeks, the enzyme function of the fetal cells within the fluid may be tested. The amniotic fluid may also be tested because the presence of some substances within it may suggest a metabolic disorder.

Amniocentesis and CVS can be used in the identification of genetic and chromosomal abnormalities.

However, these types of techniques do involve some risk of miscarriage or damage to the fetus.

More recently, less invasive tests have been developed. One such example is the aptly named non-invasive prenatal testing (NIPT) which involves first and second trimester serum screening using a sample of the mother's blood. Cell-free DNA testing is another example that looks at the baby's DNA in the mother's blood.

Newborn screening

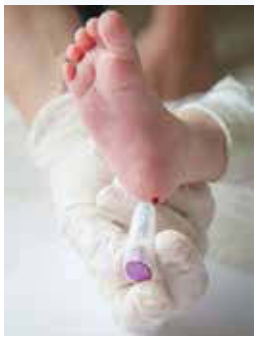

FIGURE 2.107 The heel prick test

Does a newborn baby have PKU, hypothyroidism or cystic fibrosis?

Australian state screening laboratories test newborn babies for metabolic disorders such as phenylketonuria (PKU) and galactosaemia, and other disorders such as cystic fibrosis and hypothyroidism, as outlined in table 2.10. One way these tests are performed is through a heel prick test (or Guthrie test). This early testing allows intervention that may increase the chance of successful treatment. The problem, untreated symptoms and incidence of these disorders is also shown in table 2.10.

prenatal screening testing a fetus during pregnancy to detect any abnormalities

chorionic villus sampling (CVS) a type of prenatal screening in which tissue from the chorion is tested during pregnancy

amniocentesis a type of prenatal screening in which a sample is collected from the amniotic fluid around a fetus

TABLE 2.10 Screening tests for genetic disorders

Genetic disorder	Problem	Symptoms untreated	Incidence
Phenylketonuria (PKU)	Enzyme that metabolises phenylalanine to tyrosine defective or not produced	Excessive levels of phenylalanine in brain tissue can cause brain damage	1 in 10 000
Galactosaemia	Enzyme that metabolises galactose defective or not produced	Excessive levels of galactose in the blood can result in failure to thrive	1 in 40 000
Congenital hypothyroidism	Absent or poorly developed thyroid gland	Slowed growth and brain development	1 in 3500
Cystic fibrosis	Altered form of a transport protein that is not able to do its job	Respiratory and digestive problems; shortened life expectancy	1 in 2500

2.11.3 Predictive testing

If a family member has been diagnosed with a genetic condition, are you likely to develop this condition later in life?

Predictive testing can be used to detect genetic disorders that may be evident after birth — often later in life. This type of testing can help identify mutations that increase your chance of developing disorders with a genetic basis, such as breast cancer (BRCA1 or BRCA2 mutations) and Alzheimer's disease (variant of APOE gene).

Another example of this testing can be performed for Huntington's disease. Huntington's disease (HD) is an autosomal dominant inherited brain disorder that causes specific cells in the brain to die. The HD mutation results from a three-base sequence (for example, C-A-G) repeated many times (triplet repeat expansion). Although the mutation is present at birth, symptoms do not usually appear until adulthood. By this time, the person may have already had children of their own. Although the disease still has no cure, predictive testing provides affected individuals with knowledge of their status for the disease.

SCIENCE AS A HUMAN ENDEAVOUR: Genetic counselling

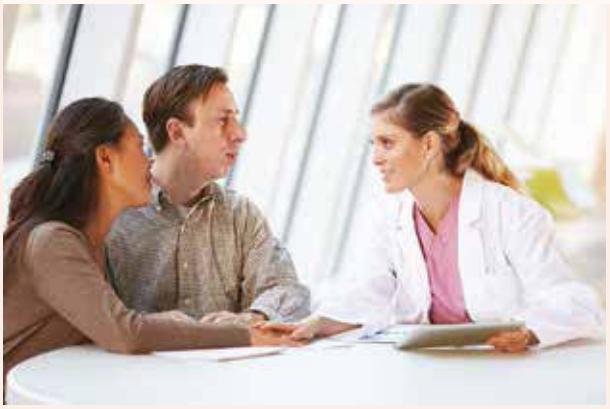

FIGURE 2.108 Genetic counsellors are important in the processes around genetic testing.

Genetic counselling involves helping individuals, couples and families understand and adjust to the implications of a genetically related health condition. Genetic counsellors can work directly with patients and their families. They also often work in hospitals in collaboration with medical specialists. Genetic counsellors may help with questions such as:

- We're thinking about starting a family, should we be genetically tested?
- What is the genetic condition and what are its related risks?
- What does the genetic test entail?
- What will the genetic test tell me?
- What do the results of the genetic test mean to me — and to my family?
- Now I have the results, what next?
- What sort of health care decisions to I need to make?
- We need help dealing with this. What are our options? What types of support is available?

on Resources

Weblinks Cystic fibrosis and carrier screening
What is genetic counselling?
Can genetic testing services really predict your future?
New genetic testing technology for IVF embryos

2.11.4 Tools for genetic testing

Scientists use various tools in laboratories to analyse samples for genetic testing.

Gene probes

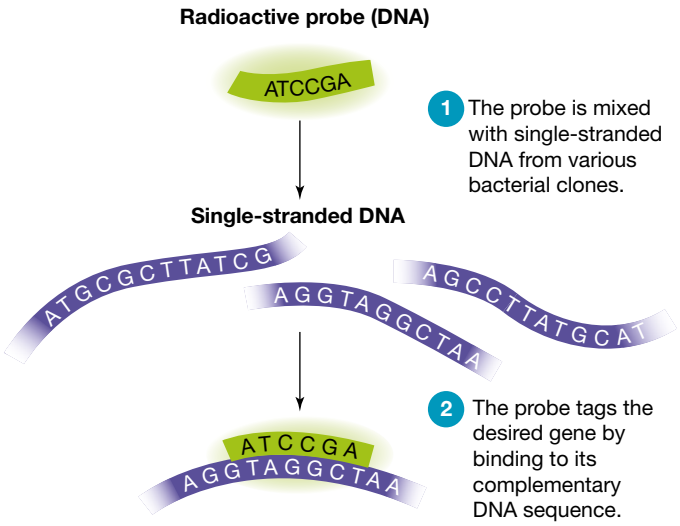

FIGURE 2.109 Probes help detect a specific sequence in DNA.

Gene probes can be used to find out if an individual is carrying an allele for a particular genetic disease. These are short sequences of DNA that contain complementary bases to the allele under investigation.

DNA from the individual being tested is extracted and the DNA strands are separated. These single DNA strands are then mixed with the appropriate gene probe. If the sample DNA and the gene probe pair up, the result is positive for the presence of that particular allele.

DNA profiling and DNA fingerprinting

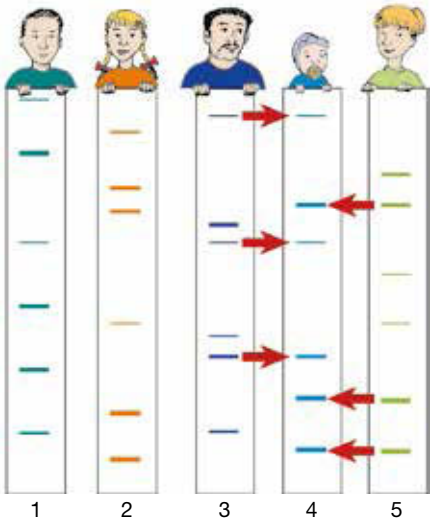

FIGURE 2.110 Who are the parents of individual 4? Are persons 1 and 2 related?

DNA fingerprinting has been useful in forensic investigations, paternity tests, evolutionary studies (to determine the relatedness of different organisms), and to search for the presence of a particular variations of a gene.

Both DNA fingerprinting and DNA profiling use patterns in repeating base sequences of DNA for identification.

DNA profiling is more commonly used today and involves the use of gel electrophoresis to sort DNA fragments on the basis of their size and charge. In DNA profiling, PCR is used to produce multiple copies of the specific repeating base sequence. This is because it requires less DNA, is faster, provides more easily interpreted patterns, uses fluorescent labelled probes rather than radioactively labelled probes, and is able to distinguish between allele sequences of just one pair.

EXTENSION: DNA chips

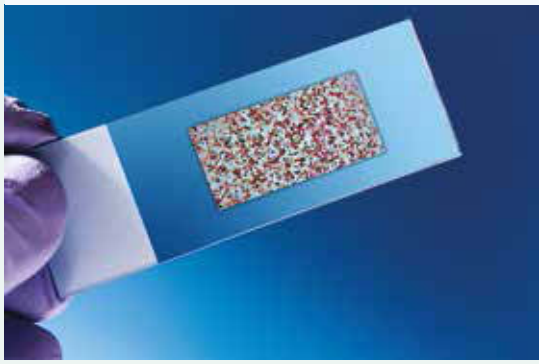

FIGURE 2.111 A DNA chip

DNA chips or DNA microarrays enable the presence of a range of gene variations to be investigated at the same time. DNA chips can measure expression levels of a large number of genes simultaneously, and determine the genotype in multiple regions of a genome.

DNA chips are made up of probes consisting of short fragments of selected genes attached to a wafer. Adding a sample of an individual's DNA to a particular type of DNA chip will result in a 'light up' response in the presence of one of the genes being tested for. This positive response is caused by the matching DNA locking onto the relevant probe on the chip. For example, a chip that contains probes for cystic fibrosis will only lock onto the cystic fibrosis gene (allele) within the DNA sample.

on Resources

Weblink DNA chip

2.11.5 Implications of genetic testing

Genetic tests can be used for the diagnosis, prediction or predisposition to particular genetic diseases or other inherited traits.

DISCUSSION

Should embryos be screened for their potential of carrying specific genetic disorders? If they are, what happens if the genetic test is positive? If prenatal diagnosis of the fetus during pregnancy identified the presence of an allele that codes for a genetic disorder, what are the consequences of knowing this information? Likewise, if the blood of a newborn baby tests positive for PKU, how may this information be used?

The construction of DNA databases, applications of bioinformatics and increased availability of other types of DNA profiling techniques will open up many new questions, problems and issues. Who owns the resulting genetic information and decides what is done with it? Who should make these decisions? Who should access the information? Could insurance companies or employers reject individuals based on genetic testing results?

DISCUSSION

Read the following headlines and discuss your thoughts related to these. You may wish to research the topics.

FIGURE 2.112 Headlines around genetic testing

A Harvard scientist is developing a DNA-based dating app to reduce genetic disease. Critics call it eugenics.

Should you get tested for the breast cancer genes?

How to protect your DNA data before and after taking an at-home test

DIY genetic testing can unveil the mystery of your ancestry — but what happens to your data?

Can genetic testing services really predict your future?

Harmful or helpful? Researchers urge caution on genetic testing for children

Employees jump at genetic testing. Is that a good thing?

2.11.6 Genetic ancestry testing

How much do you want to know about your family and its history? Family historians used to search through documents in archives in their quest to find out more about their ancestral roots. Advances in both information technology and genetic technology have changed not only the information that they can now gain, but also the manner in which it is obtained — and shared. As a result of increased access to DNA tests, digitised documents, shared databases and pedigree charts, the landscape of identity of genealogy itself is changing.

Genetic genealogy involves the use of genetic tests (as well as traditional genealogical methods) to infer biological relationships (rather than only historical) between individuals. Because we do not inherit all of the genes of all of our ancestors, our genetic lines of descent can differ from the previous identity stories told by family historians. This pattern is expected due to the way in which DNA is inherited between generations.

Implications of genetic ancestry testing

While the number of people using genetic ancestry testing continues to increase, so do the issues that surround it. Some issues relate to ownership and privacy. For example, what is done with the genetic information and who has access to it? Also, if a family member is tested, much of the genetic information of other family members can also be inferred. Unexpected results also create issues. Some individuals, for example, have found out that they were not biologically related to the family that they thought they were, or have found family that they didn't know that they were related to. Is this technology regulated? What, if any, obligations do the companies that perform genetic ancestry testing have towards the individual, their families and global communities?

genetic genealogy the use of DNA along with other genealogical tests to infer relatedness between individuals

on Resources

eWorkbook	Genetic testing (ewbk-5329)
Weblink	The limits of ancestry DNA tests, explained
assesson	Additional automatically marked question sets

2.11 Exercise

learnon

To answer questions online and to receive **immediate feedback** and **sample responses** for every question, go to your learnON title at www.jacplus.com.au.

Select your pathway

LEVEL 1	LEVEL 2	LEVEL 3
Questions	Questions	Questions
1, 4, 6, 11	2, 5, 7, 8, 12, 14	3, 9, 10, 13, 15, 16

Remember and understand

1. State whether the following statements are true or false. Rewrite any false statements to make them true.
   a. Genetic tests can provide information that can be used in the diagnosis, prediction or predisposition to particular genetic diseases or other inherited traits.
   b. Genetic tests can be used in carrier screening for genetic mutations, but not for gender determination.
   c. Carrier testing can be used to determine the presence for the allele for a recessive trait.
   d. Prenatal screening tests are used to detect genetic disorders in newborn babies.
   e. Amniocentesis and chorionic villus sampling can be used in the identification of chromosomal abnormalities.
   f. If you receive a positive result for a genetic disorder using predictive testing, you will develop the disorder.

2. Match the genetic test to the question it may resolve in the following table.

Genetic test	Question
a. Carrier testing	A. Although I'm still pregnant, can I check if my baby has any chromosomal abnormalities?
b. Newborn screening	B. Am I a carrier of an allele for a recessive genetic disorder?
c. Predictive screening	C. Before implanting my IVF embryo, can I check if it has any significant genetic disorders?
d. Preimplantation screening	D. Does my newborn baby have any genetic disorders associated with beneficial early intervention?
e. Prenatal screening	E. My grandmother had breast cancer. Can I check if it had a genetic basis and if I carry the BRCA mutation?

3.

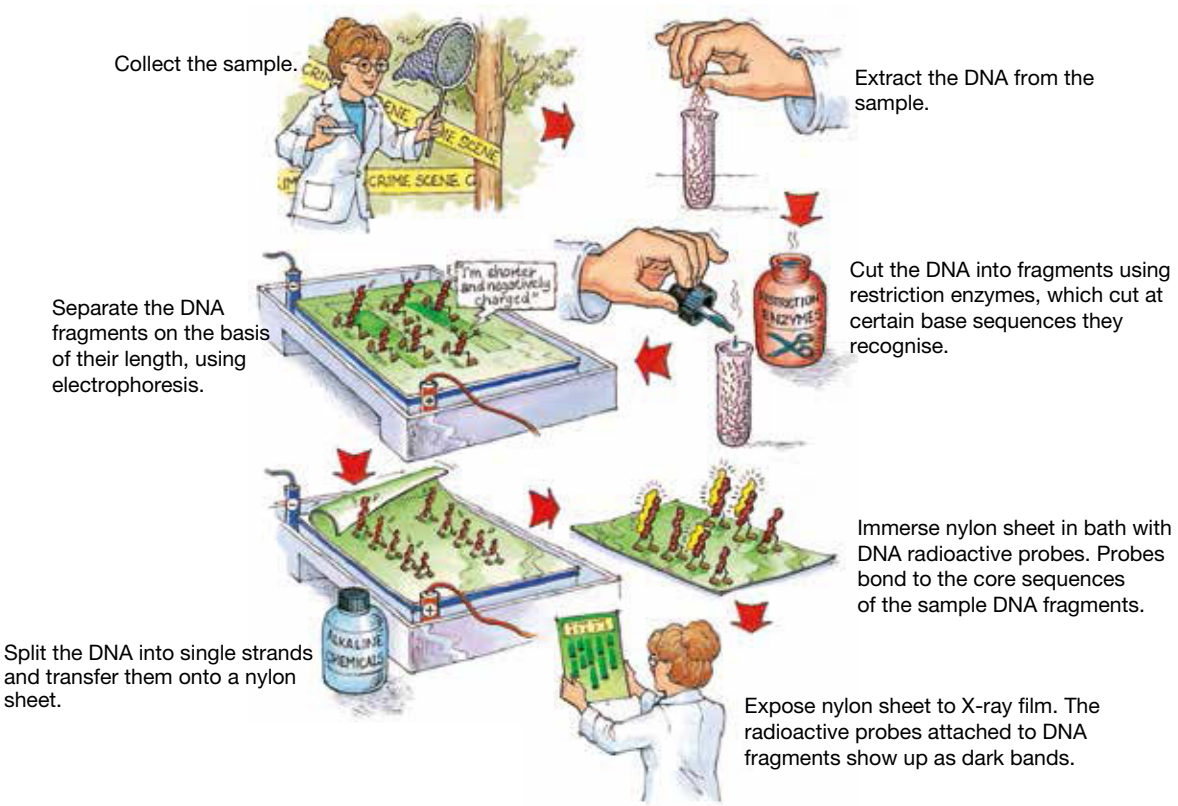

Use the information in the text on DNA fingerprinting and profiling, and in the following DNA fingerprinting figure to explain how this process may allow for genetic disorders to be diagnosed.

4. Suggest six reasons for using genetic tests.
5. State three genetic disorder screening tests performed on newborn babies and explain why these tests are important.
6. Outline similarities and differences between chorionic villus sampling and amniocentesis.
7. a. List four reasons for using DNA fingerprinting.
   b. Distinguish between DNA fingerprinting and DNA profiling.

Apply and analyse

8. SIS Suggest ways in which information from genetic tests may be used by organisations such as insurance companies, medical facilities and workplaces.

9.

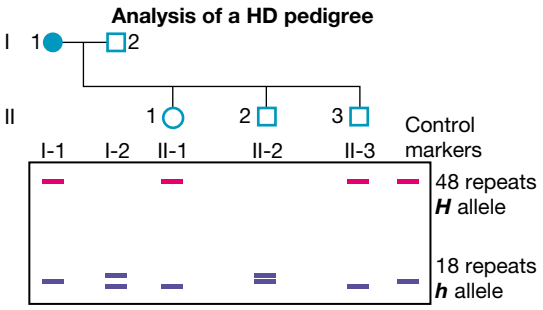

SIS The symptoms of the autosomal dominant inherited disorder Huntington's disease (HD) don't usually appear until the affected person is over 30 years old. Predictive testing can be carried out to determine an individual's genetic status. In the following figure, *H* represents the faulty HD allele and *h* the normal allele. The mother, I-1, is currently showing the symptoms of HD and has the genotype *Hh*.

   a. Suggest the genotype of the following.
      i. Individual II-3
      ii. Individual I-2
   b. Suggest whether the children are likely to develop HD. Justify your response.
   c. Find out more about HD and current related research and issues.

10.

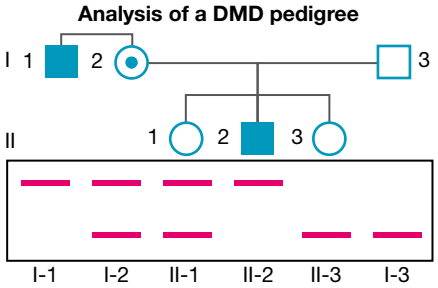

SIS Duchenne muscular dystrophy (DMD) is an inherited X-linked recessive disorder. The provided figure shows a pedigree and RFLP patterns that were obtained using a direct gene probe. Those individuals affected are shaded.

   a. State the individuals with DMD.
   b. Describe the RFLP pattern of those individuals with DMD.
   c. If the mother, I-2, is a carrier of the DMD gene, which of her daughters is also a carrier?
   d. Is the father, I-3, a carrier of the DMD gene? Explain.

11.

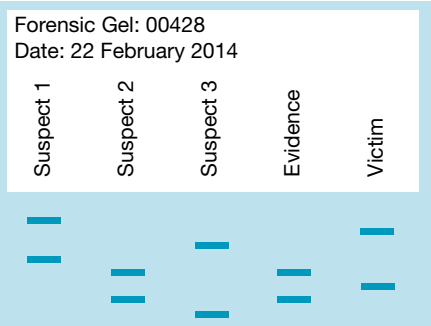

The provided diagram shows the DNA fingerprint of a victim, the DNA fingerprint from evidence taken from her body after an attack, and the DNA fingerprints of three suspects.

   a. Using the information in the DNA fingerprints, which of the three suspects is most likely to be guilty of the crime against the victim?
   b. Give reasons for your response to part (a).
   c. Suggest why a sample was taken from the victim as well as the foreign DNA sample being collected from her body.
   d. i. State some other forensic diagnostic tools that exist to identify those guilty of crimes.
      ii. How do these compare with DNA fingerprinting?

Evaluate and create

12. What is thalassaemia? Research the screening and diagnostic tests for this genetic disorder. Find out more about the Thalassaemia Society and its involvement in genetic counselling. Create a visual representation of your findings.
13. SIS Suggest implications of patenting any of the following.
   a. Genes
   b. Gene products
   c. Specific drugs that target a gene or gene products
14. What are bioethics and how do they relate to genetic testing? Research the use of a particular type of genetic testing. When involved in a bioethical discussion, you need to consider the questions listed in the following figure.

1 What is the issue?
2 Who will be affected by the issue?
3 What are the positive points of view? (Who or what benefits, and why and how?)
4 What are the negative points of view? (Who or what is disadvantaged, and why and how?)
5 What are some of the possible alternatives?
6 How may these alternatives affect those involved?
7 What is a possible solution that may be acceptable to those involved?
8 What is your opinion on the issue?

15. a. Find out what types of genetic testing occur in Australia.
    b. Are there any laws, rules or regulations associated with genetic testing? If so, what are they?
    c. List examples of different views and perspectives on genetic testing.
    d. Suggest why there are differing views.
16. Use the **New genetic testing technology for IVF embryos** weblink (available in the Resource tab) to answer the following questions.
    a. What does PGD stand for?
    b. What does the PGD test identify in embryos? Include four specific examples in your response.
    c. Outline the opportunity that this test offers families with histories of genetic disorders.
    d. Outline a negative aspect of the PGD test.
    e. At which stage is the embryo when a single cell is removed from it?
    f. Are you aware of any bias in the article? How many different perspectives were included? If you were to write the article, what other information or details might you include?

Fully worked solutions and sample responses are available on your digital formats.

2.12 Biotechnological tools to edit the genome

LEARNING INTENTION

At the end of this subtopic you will be able to provide examples of how advances in our scientific understanding have led to the development of a variety of biotechnological tools, techniques and applications.

Are we in the middle of a molecular biology and biotechnology revolution? What new discoveries will the future bring and what implications will they have on our lives?

2.12.1 Biotechnological revolution

Human genes in bacteria? Insect genes in plants? Cotton plants producing granules of plastic for ultra-warm fibre? While these may sound bizarre, they already exist.

We are living in a time of biological and technological revolution. Advances in our scientific understanding are often a result of developments in technology and technological advances. Such advances in biotechnology are gathering momentum so fast that our lives will never be the same. We are speeding towards a future in which science fiction is no longer fiction.

2.12.2 Just science fiction?

If you saw the movie *Jurassic Park*, you may recall the scene in which scientists extract dinosaur DNA from mosquitoes that had been trapped in amber. They place this prehistoric DNA (with a mix from some other living organisms to fill the gaps) into surrogate eggs. While the science in *Jurassic Park* has more than a few holes in it, we do have (and are still developing) technologies to mix the DNA from different species together, and clone genes, some types of tissues and organs, and entire organisms. We are also able to manipulate the DNA of organisms so that they make proteins and possess features that they previously did not.

2.12.3 Genetic engineering – tools and techniques

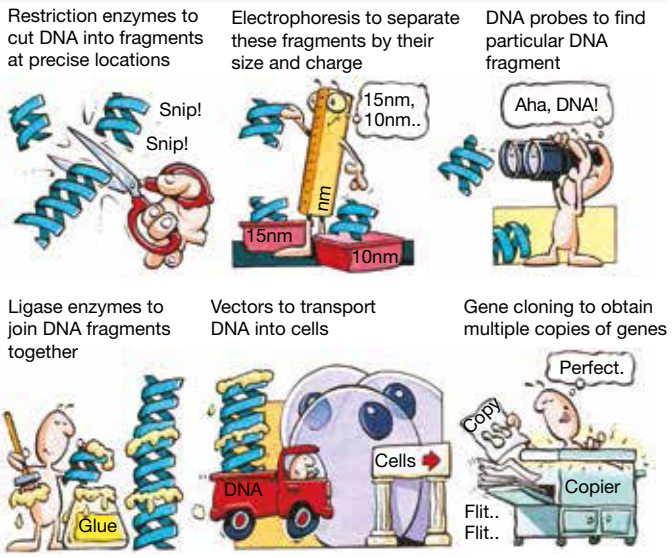

FIGURE 2.113 Genetic engineering tools

Genetic engineering is one type of biotechnology that involves working with DNA, the genetic material located within cells. **Genetic engineers** use specialised tools and techniques to cut, join, copy and separate DNA. These are outlined in table 2.11 and figure 2.113.

genetic engineering one type of biotechnology that involves working with DNA

genetic engineers scientists who use special tools to cut, join, copy and separate DNA

TABLE 2.11 Different tools in genetic engineering

Tool	Job
CRISPR-Cas9	Edits sections of DNA
Bacterial plasmids	Gene cloning
Restriction enzymes	Cuts DNA into fragments at precise locations
Electrophoresis	Separates DNA fragments by their size
DNA probes	Finds specific DNA fragments
Ligase	Joins DNA fragments
Vectors	Transports DNA into cells
Polymerase chain reaction (PCR)	Amplify (make large quantities) of specific DNA

ACTIVITY: Science fiction and genetics

Find out more about careers in genomics and genetic engineering, and research science fiction stories that include inheritance of interesting traits or genetic engineering. Based on your research, construct your own science fiction story about how knowledge of genetics may change our lives in the future. Share your work as a short story, animation or multimedia movie.

restriction enzymes enzymes that cut DNA at specific base sequences (recognition sites)

DNA ligase an enzyme that joins DNA fragments together

recombinant DNA a molecule of DNA that contains fragments from more than one source

Restriction enzymes and DNA ligases

Need to cut and paste DNA? Genetic engineers use two types of enzymes as tools to achieve this.

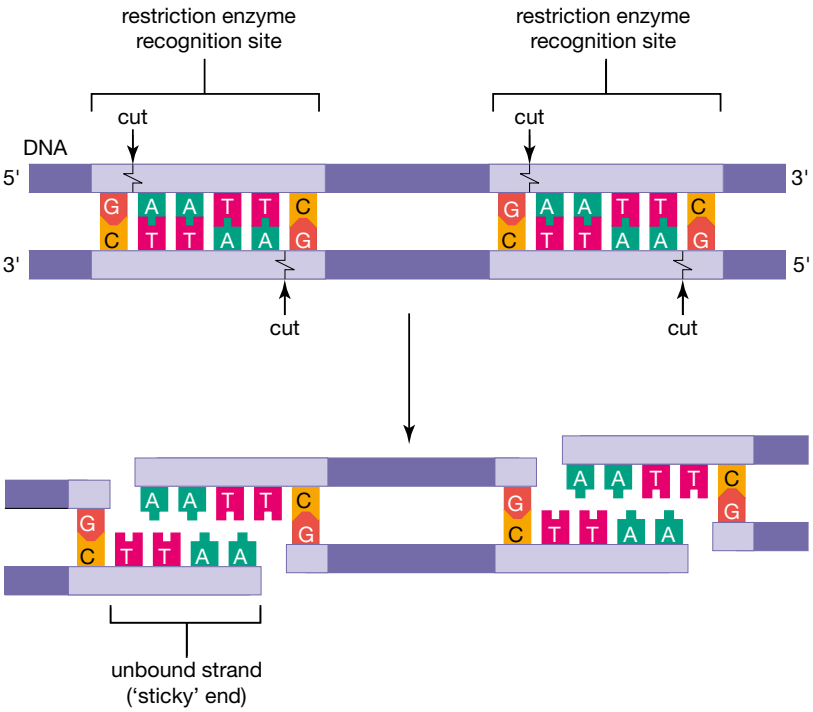

FIGURE 2.114 Cutting with restriction enzymes

Restriction enzymes (also known as endonucleases) act like scissors, cutting the double-stranded DNA molecule at a specific recognition site. Each restriction enzyme has its own particular DNA sequence that it cuts at. As a result of this cutting, two overhanging ends ('sticky ends') that expose nucleotide bases at each end may be produced.

If the same restriction enzyme is used to cut another sample of DNA, the DNA fragments will have complementary 'sticky ends'. Like glue, **DNA ligase** can join these DNA fragments together. If the fragments were from different sources, **recombinant DNA** has been produced.

Polymerase chain reaction (PCR)

Need more DNA? No problem! As introduced in section 2.6.6 and shown in figure 2.56, PCR is a technique that can be used to produce large quantities from an original DNA sample. PCR takes place in a thermal cycler. Three steps (denaturation, annealing and elongation) are repeated each cycle. While one cycle can yield two identical copies, 30 cycles can produce over a billion identical copies of the original DNA.

Gel electrophoresis

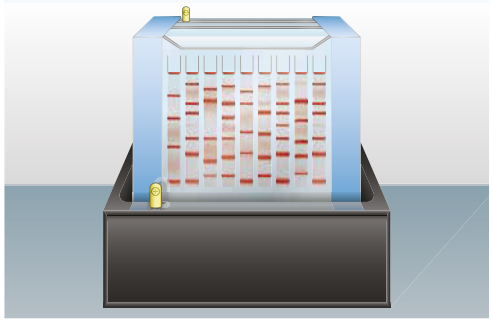

FIGURE 2.115 Gel electrophoresis separates DNA based on size

Gel electrophoresis is a technique that is used to separate molecules based on their physical properties such as their size and electric charge. This technique can be used to separate DNA fragments that have been cut into different sizes by restriction enzymes. DNA markers (DNA molecules with a known size) can be used as standards to estimate the size of the DNA fragments.

An electrical current forces the DNA fragments to move through the pores of the gel. As the negatively charged DNA moves towards the positive electrode, the smaller DNA fragments move faster than the larger DNA fragments.

Vectors and gene guns

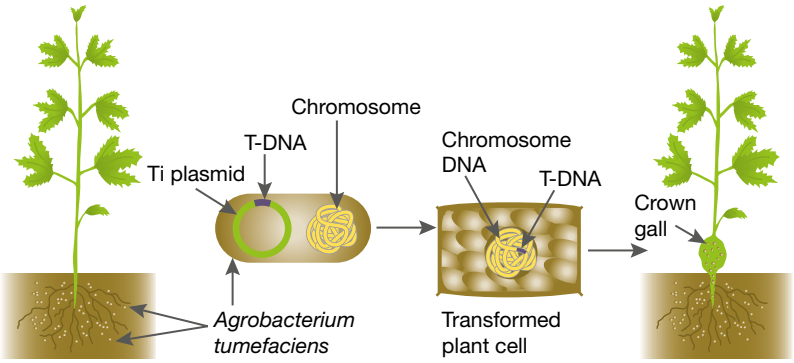

FIGURE 2.116 Inserting foreign DNA into plants

Agrobacterium tumefaciens is a soil bacterium. This bacterium is able to get inside and infect many plants, such as vines and fruit trees. In doing so, it transfers a tiny piece of its DNA into the host cell. This programs the host cell to make chemical compounds for the sneaky bacterium to feed on. Genetic engineers saw the possibility of using this bacterium as a vector to carry the genes they wanted from one plant into another.

Other kinds of bacteria and viruses act as vectors and carry genetic information from one organism (or one synthesised to be like that organism) to another organism.

Vectors can be used to carry genes for producing protein in soybean and sunflower plants, enzymes to control chemical processes, or compounds that keep insects or pathogenic viruses at bay.

gel electrophoresis a technique used to separate molecules based on their size through an agarose gel

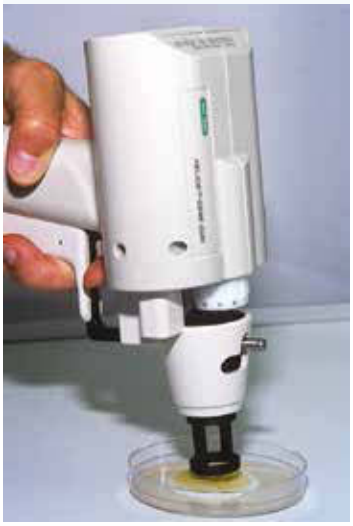

FIGURE 2.117 Gene guns can be used to insert DNA into cells.

Gene guns have also been used to insert foreign genes into plant tissues. Fine particles of gold are coated with the DNA and shot into the cells. Some cells are killed in the process, but some survive. The surviving cells multiple by mitosis and can develop into complete plants with an altered genotype. Many plant crops such as maize and soybean have had favourable genes added to them in this way.

on Resources

Video eLessons Sample preparation for DNA electrophoresis (eles-2699)
DNA amplification (eles-4164)
Restriction enzymes (eles-4212)

Weblinks PCR
Electrophoresis

2.12.4 Some applications of gene technology

Genetically modified organisms

Do you want your tomatoes to be frost resistant? Just add the genes from Arctic fish! The addition of genes from Arctic fish to the genome of tomato plants is example of **recombinant DNA technology**. The DNA has been recombined. The feature coded for by the foreign gene is then expressed by its new host — so no more tomato 'frostbite'!

Genetically modified organisms (GMO) contain artificially altered DNA. They may have had an existing gene altered, deleted, or 'switched off' — or a foreign gene added. If the foreign gene has come from a different species, such as the frost resistant tomato just mentioned, the result would be a **transgenic organism**.

Table 2.12 provides some examples of ways in which the genomes of genetically modified organisms may be altered, and some reasons for doing it.

TABLE 2.12 Why do we genetically modify?

What's the change?	Why do it?	What's an example?
Existing gene altered	To alter the expression of a gene	Plants making more protein; gene therapy; growth hormone
Existing gene deleted or 'switched off'	Prevents the expression of a particular trait	Control ripening in fruit (e.g. Flavr-Savr tomato) to extend shelf life
Foreign gene added	A trait associated with the donor gene may be expressed	Bacteria with human gene inserted into their DNA make human insulin

Genetic manipulation techniques are now widely used. For example:

- Crop plants can be genetically engineered to grow in a variety of conditions, or even to make their own insecticide so that they are pest resistant!
- The shelf life of fruit such as tomatoes can be extended by switching off the ripening gene in tomatoes.
- The addition of the genes that code for proteins such as insulin, clotting factor VIII or growth hormone can be put into microbes (such as bacteria and yeast) so that they become tiny protein-producing factories.

recombinant DNA technology technology that can form DNA that does not exist naturally, by combining DNA sequences that would not normally occur together

genetically modified organism a organism where the genome has been altered

transgenic organism an organism with genetic information from another species in its genome

DISCUSSION

a. Use the internet to identify five examples of genetically modified food.
b. Research these GM foods and summarise your findings.
c. Would you eat genetically manipulated food? Why or why not?
d. Discuss your views with others.

Cloning

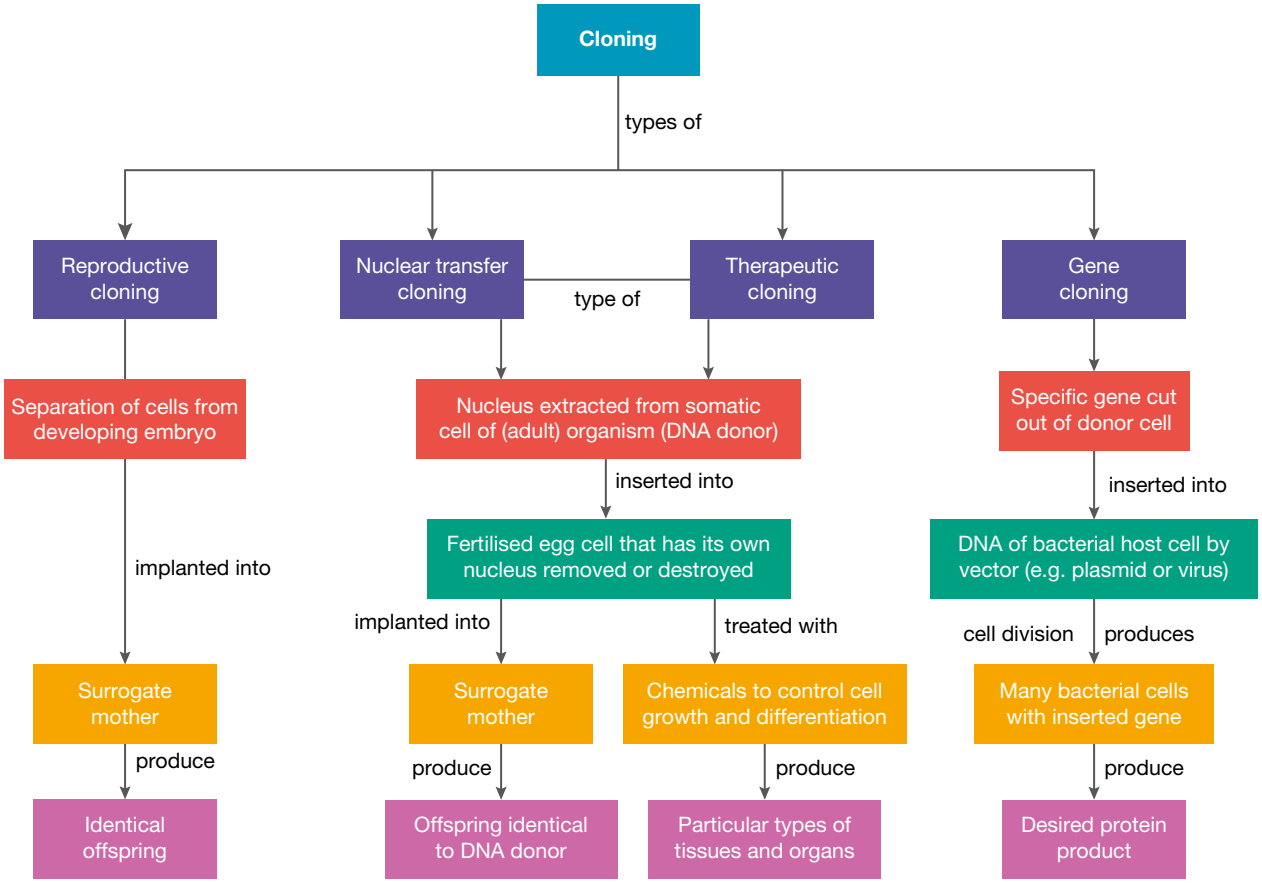

FIGURE 2.118 Various techniques are involved in cloning.

Gene cloning

As can be seen in figure 2.118, a variety of different types of cloning are possible. Gene cloning involves making multiple copies of genes. More copies of the gene means more potential production of the protein that it codes for.

An example of gene cloning is when the gene that codes for a specific protein is inserted into circular pieces of DNA, known as plasmids, in bacteria.

Bacteria with these altered plasmids can then act as micro factories and produce considerable quantities of proteins, such as insulin for diabetics and the clotting factor VIII for haemophiliacs.

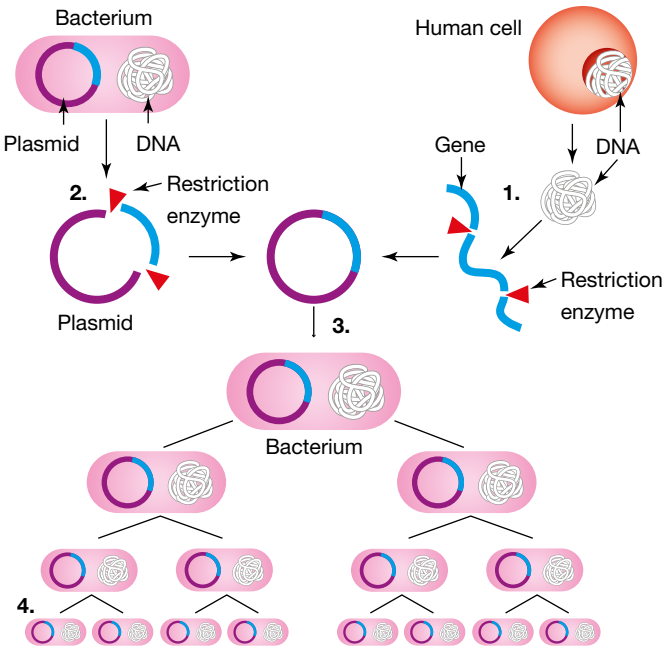

FIGURE 2.119 Bacteria with the human gene inserted into their DNA make human insulin.

Nuclear transfer cloning

SCIENCE AS A HUMAN ENDEAVOUR: The story of Dolly the sheep

The story of Dolly the sheep began at the Roslin Institute in Scotland or, more specifically, as a single cell from the udder of a ewe. Follow her story in the diagram in figure 2.120.

Dolly made history as the first mammal to be cloned from a single adult cell using somatic cell nuclear transfer. Until then, biologists did not believe that once a cell had developed and become specialised, it could be reprogrammed to become different.

A group of cells that come from a single cell by repeated mitosis have the same genetic coding as each other. They are clones of each other. All of Dolly's cells came from the original fusion of an unfertilised egg and DNA from an udder cell. Because no genetic input came from another sheep, Dolly was a clone of the parent ewe from which the udder cell came.

During her life, Dolly gave birth to six lambs. Other clones of Dolly were also created, many of which are still alive today. While Dolly was the first cloned mammal, this paved the way for the cloning of other mammals including pigs and horses.

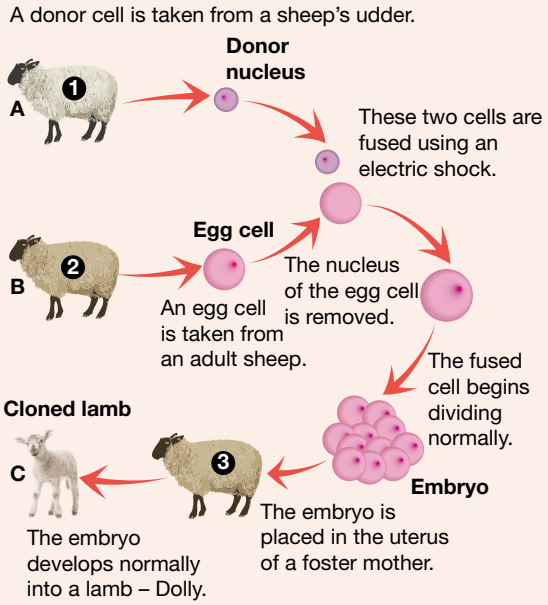

FIGURE 2.120 How Dolly the sheep was created

DISCUSSION

While the cloning of mammals has been performed since the 1990s, no humans are yet to be cloned.

Do you think human cloning should be used? Outline and discuss advantages and disadvantages around this, and your thoughts about this as a possible technology.

on Resources

- **Video eLesson** Ancient resurrection (eles-1070)
- **Weblink** Click and clone

2.12.5 Gene therapy and CRISPR-Cas9

The goal of **gene therapy** is to use genes to treat or prevent disease. This experimental technique could be used to introduce a new gene, or to inactivate or replace an allele responsible for a genetic disorder.

While there has been success in some cystic fibrosis trials, there have also been complications. Issues have arisen with the use of some types of viruses as vectors to deliver the new genetic material into humans, and serious health risks to the human patients involved have also developed.

Because gene therapy has the potential to alter an individual's DNA, it has also raised a variety of ethical concerns. Some of these relate to the decision regarding which genes can or should be tampered with — and also whether changes should only be performed on somatic cells.

Although gene therapy is still experimental, other technologies are being developed that may alter this in the near future. One of these is called CRISPR-Cas9.

gene therapy altering genes with the intention to treat or prevent disease

CRISPR — need your genome edited?

CRISPR — clustered regularly interspaced short palindromic repeats — is an example of a technology that has been developed for genome editing. This technology exploits a quirk in the immune systems of bacteria.

Bacteria capture snips of DNA from invading viruses and then display them as DNA segments called CRISPR arrays. These essentially serve as a gallery of criminal mug shots. If a future attack matches a mug shot in the gallery, the bacteria produces RNA segments that target the invader's DNA. An enzyme, such as Cas9, then chops up the viral DNA and neutralises the threat.

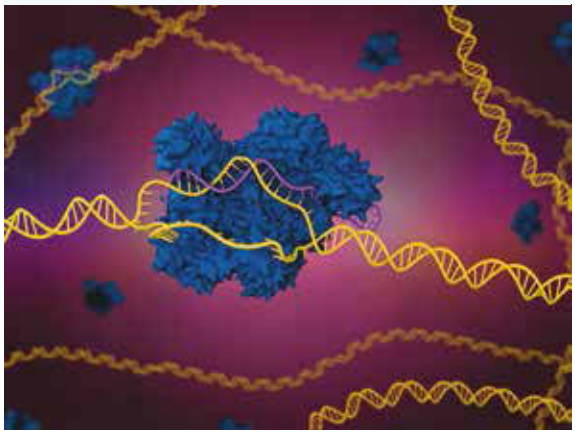

FIGURE 1.121 A target sequence (in purple) allows for the DNA to be cut at a specific location.

CRISPR technologies have allowed us to:

- edit genomes quickly and cheaply, with the potential to delete or add genes to genomes and to control which genes get expressed
- determine the function of different genes by targeting and silencing genes and seeing what traits are affected.

CRISPR concerns

While much excitement surrounds the potential of CRISPR technology, concerns also exist. In some situations the Cas9 enzymes have misfired and edited DNA in unexpected places. Could the use of CRISPR result in not just the editing of an individual's genome, or even just the next generation, but the altering of genomes of entire species?

ACTIVITY: Media articles and gene technologies

In a group, compile a folio of about ten journal and other media articles relating to gene technology. Make sure you note the date and source of each one. Each person will choose an article to analyse. In your analysis include:

a. the kind of gene technology being reported on
b. a simple description or explanation of the particular example of technology
c. any issues relating to the example.

DISCUSSION

Do-it-yourself creation kits

Imagine if everyone was able to access genetic engineering tools to create and develop new forms of life. Imagine being able to create new plants for your garden, and pets that you can currently only dream about. Will designing genomes become a personal thing — a type of art form or expression of creativity?

What sorts of biotechnology games will be designed and produced? What sorts of lessons and learning may young children get from creating their own organisms to watch grow and interact with? Should rules and regulations be put in place for this new biotechnology? What sort of rules and regulations? Who should make them? How can they be enforced?

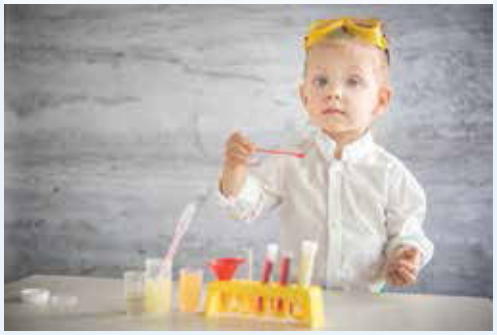

FIGURE 1.122 Should you be able to use do-it-yourself creation kits?

on Resources

eWorkbook Manipulating DNA (ewbk-5331)

Weblinks How CRISPR lets us edit DNA — Jennifer Doudna
What is CRISPR?
CRISPR in Australia
What you need to know about CRISPR — Ellen Jorgensen
Biotechnology timeline

assesson Additional automatically marked question sets

2.12 Exercise

learnon

To answer questions online and to receive **immediate feedback** and **sample responses** for every question, go to your learnON title at www.jacplus.com.au.

Select your pathway

LEVEL 1	LEVEL 2	LEVEL 3
Questions	Questions	Questions
1, 2, 4	3, 6, 8, 9	5, 7, 10, 11

Remember and understand

1. State whether the following statements are true or false. Rewrite any false statements to make them true.
   a. Genetic engineering is a type of biotechnology that involves working with DNA, the genetic material located in cells.
   b. The human gene for insulin can be inserted into bacteria so that they make human insulin.
   c. Restriction enzymes are used to paste DNA fragments together.
   d. Vectors can be used to transport DNA into cells.
   e. All transgenic organisms are genetically modified.
   f. All genetically modified organisms are transgenic.
   g. The goal of gene therapy is to use genes to treat or prevent disease.
   h. Gene therapy is currently being used as an effective and safe treatment for genetic diseases.
   i. CRISPR technology has been developed for genome editing.
   j. Gene cloning can be used to make multiple copies of genes.
2. Match the tool with its job in the following table.

Tool	Job
a. DNA ligase	A. Separates DNA fragments by their size
b. DNA probes	B. Amplifies (makes large quantities) of specific DNA
c. Electrophoresis	C. Cut DNA into fragments at precise locations
d. PCR	D. Find specific DNA fragments
e. Restriction enzymes	E. Join DNA fragments
f. Vectors	F. Transport DNA into cells

3. Describe two methods that can be used transfer foreign genes into other organisms.
4. a. What is CRISPR the abbreviation for?
   b. Describe the link between bacteria and CRISPR.
   c. Identify the key use of CRISPR technology.

Apply and analyse

5. Distinguish between the following terms.
   a. Genetically modified organism and transgenic organism
   b. Gene cloning and gene therapy
   c. Nuclear transfer cloning and reproductive cloning
   d. Gel electrophoresis and PCR
6. Draw a simple flow diagram to summarise how bacteria are used to produce insulin that people with diabetes can use.
7. Refer to figure 2.120 showing Dolly's creation.
   a. Why Dolly was famous?
   b. Describe what had to be done to the unfertilised egg taken from ewe number 2.
   c. Describe how the donor cell DNA (from ewe 1) got inside the empty cell from ewe 2.
   d. State ewe 3's role.
   e. Explain why Dolly is called a clone.
   f. Identify which ewe was the original Dolly.
   g. Does Dolly have any genetic material from a ram (male sheep)? Explain.

Evaluate and create

8. SIS Clearly outline an investigation on how CRISPR may be used to edit out a faulty gene. Ensure your method is clear.
9. Since Dolly, other animals have also been cloned. Find out more about the cloning of at least one other animal. Report on the following.
   a. The reasons for cloning that particular animal
   b. How the animal was cloned
   c. The advantages and disadvantages associated with the cloning of the animal
10. SIS Mutants or miracles? Scientists have genetically modified cattle so they do not have horns. Use the internet to find out how this was achieved, and the advantages and disadvantages of using gene technology for this purpose. Report your findings on this topic, and explain and justify your opinion.
11. SIS Imagine you are a genetic engineer who is tasked is to design an organism that you think would have a good chance of surviving on Mars.
    a. Find out the environmental conditions on Mars and think about what sort of life form could survive there.
    b. Provide detailed plans of the design of your organism.

Fully worked solutions and sample responses are available on your digital formats.

2.13 Interwoven stories of DNA and the genome

LEARNING INTENTION

At the end of this subtopic you will be able to provide examples of how our understanding of DNA and our genome have changed over time.

2.13.1 Hologenome theory of evolution

Did you know that your DNA contains a wonderful tapestry of not just your human ancestry but also other genomes?

Although we may consider ourselves as being 'purely human', our definition of 'human' may require some revision. As with other plants and animals, we contain DNA from a variety of sources. The hologenome theory of evolution emphasises the role that microorganisms have within our evolution.

Microorganisms (microbiota) living within and on their hosts (such as plants or animals) can be described as symbionts. Symbionts are organisms that live in a **symbiotic** relationship — such as when different species live together and function

symbiotic a very close relationship between two organisms of different species

in close association with each other. Collectively, a host and all their microbiota make up a **holobiont**. Some scientists propose this to as be a unit of selection in evolution.

The combined genomes of the host and its microbes make up the **hologenome**. Genetic variation within the holobiont may occur in both the host and the microbial symbiont genomes; this variation can be inherited by the offspring. Some of this variation may occur within existing microbes; other variation may be due to microbes newly acquired from the environment.

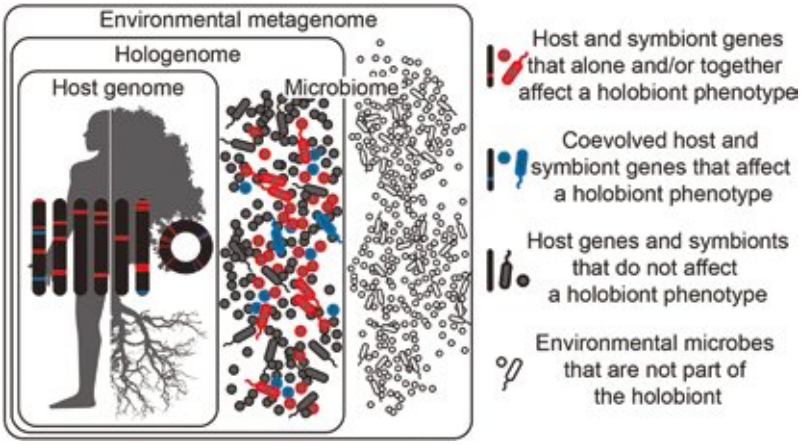

FIGURE 2.123 The relationship between the hologenome, microbiome and host geome

Some scientists consider this view as Lamarckian, because the inheritance of variation via microbes follows Lamarck's idea that traits acquired within the lifetime of the parent can be transmitted to the next generation.

holobiont a host and their associated microbiota

hologenome the sum of genetic information of a host and its microbiota

SCIENCE AS A HUMAN ENDEAVOUR: Climate change and holobionts

Some scientists have suggested that reef corals and possibly some other multicellular organisms may alter the microbial communities within their bodies to cope with environmental stresses such as those caused by climate change. More studies on this may provide some strategies we can use to help reduce the loss of biodiversity in ecosystems threatened by environmental changes related to climate change.

Scientists such as Dr Emmanuel Buschiazzo focus on marine environments and DNA. Dr Emmanuel Buschiazzo's research involved blending genomic approaches and population genetics to unravel the biology of two Caribbean coral holobionts, *Montastraea faveolata* and *Acropora palmata*.

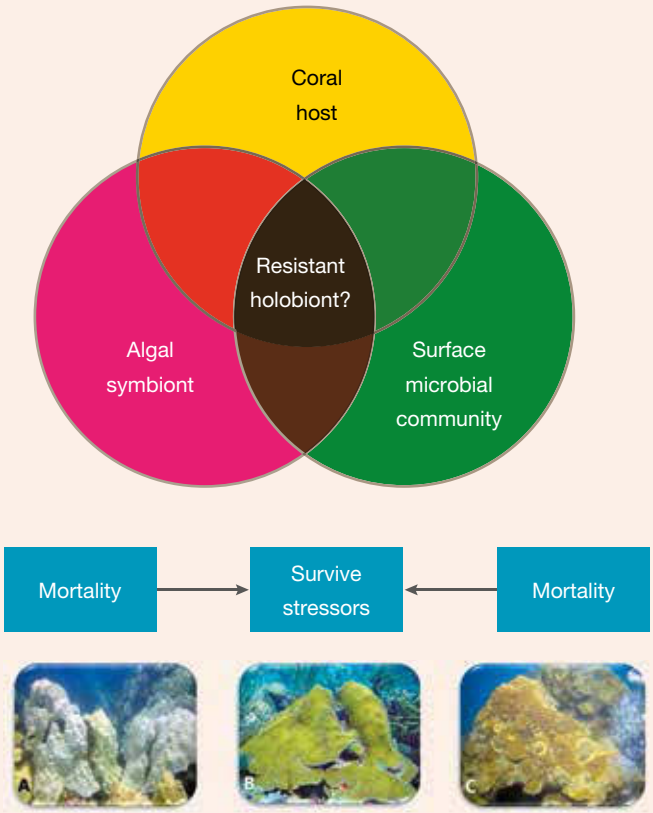

FIGURE 2.124 The relationship between various components in an ecosystem

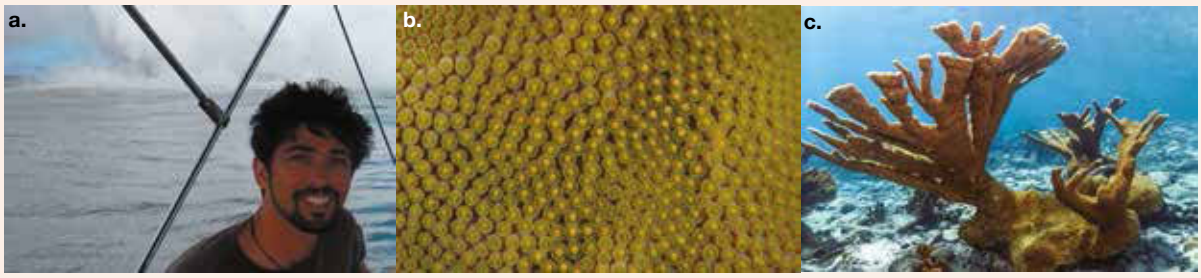

FIGURE 2.125 **a.** Dr Emmanuel Buschiazzo **b.** *Montastraea faveolata* coral **c.** *Acropora palmata* coral

DISCUSSION

If the human genome has evolved as a holobiontic union of vertebrate and virus, could plagues be considered a vital evolutionary survival tool for our descendants? What are the implications of this theory in terms of how we treat diseases and think about viral infections? Do viruses have a place not just in our present, but also in shaping our future evolution?

2.13.2 Coding and non-coding of nuclear DNA

DNA in your nucleus is made up of coding and non-coding sections. It was long thought that the non-coding DNA served no purpose. Because this DNA contained highly repetitive sections and did not code for amino acids, it was often referred to as 'junk' DNA. New technologies and discoveries, however, are fast changing our views about the non-coding DNA.

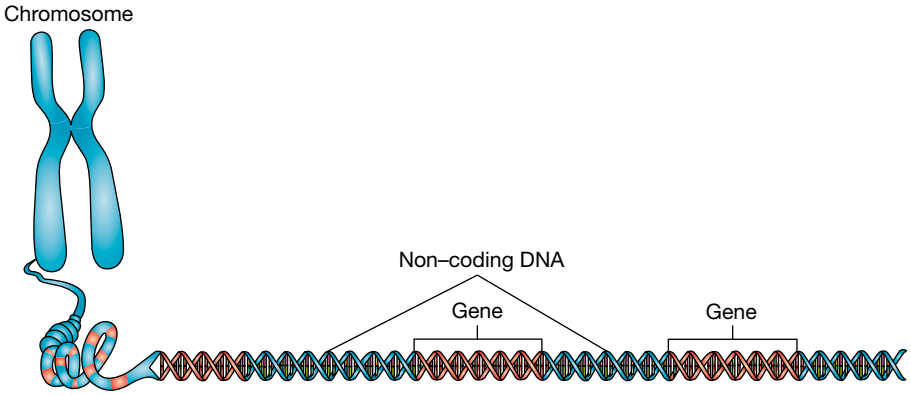

FIGURE 2.126 Coding and non-coding regions

Scientists have now discovered that some of these non-coding regions contain genes that regulate many activities, and without them, protein synthesis using the coding DNA sections would not occur.

SCIENCE AS A HUMAN ENDEAVOUR: Analysing patterns can result in new discoveries

Scientists often analyse patterns. Such analysis can lead to great discoveries and deeper scientific understanding. For example:

- When Malcolm Simons, a New Zealand-born immunologist, was testing people's tissue types, he discovered that the pattern of the 'junk' DNA surrounding MHC genes was a very good predictor of tissue type.
- The results of the Human Genome Project led to the discovery that only around 2 per cent of our DNA codes for proteins. Further research by scientists such as those involved in the ENCODE: Encyclopedia of DNA Elements project reinforced the idea that what was once considered 'junk' DNA is crucial to the way our genome works. They also proposed that some of this DNA functions as regulatory switches that turn genes on and off.

2.13.3 Viruses and jumping genes in our genome

The human immunodeficiency virus (HIV) is an example of a retrovirus. Retroviruses convert their RNA genome into DNA before implanting it into host chromosomes. If the viral genome is incorporated into the chromosomes in the host's sex cells (referred to as germline), it can become a part of the genome of future generations.

Are you aware that the incorporation of viral DNA has happened repeatedly in our own lineage? This mechanism helps to explain the varied sources of the DNA in the human genome. It also explains why about 8 per cent of our genome is composed of sequences with a viral origin.

SCIENCE AS A HUMAN ENDEAVOUR: HERVs and health

Human endogenous retroviruses (HERVs) are the most common virus-derived sequences within our genome. Bioinformatics is being used to research HERVs, HERV variations, molecular mimicry and links to human disease. Evidence suggests that HERV variations may contribute to disease susceptibility. For example, some patients with motor neuron disease (MND), multiple sclerosis, and some types of cancer and autoimmune diseases (such as multiple sclerosis) have exhibited over-expressed HERV-encoded genes. Some other HERV variations, however, can have beneficial effects. These include protection against infection by some viruses and production of several essential proteins during reproduction. For example, HERVs are involved in the production of various viral proteins that are crucial in fetal development (such as synctins) and in dampening the mother's immune system, so that it does not attack the developing fetus.

SCIENCE AS A HUMAN ENDEAVOUR: Jumping genes and Barbara McClintock

Barbara McClintock (1902–1992) was a cytogeneticist whose scientific theories (and possibly her gender) clashed with the scientific community of her early research years. McClintock investigated how chromosomes change during reproduction in maize (*Zea mays*). Maize proved to be the perfect organism for the study of transposable elements (TE) or 'jumping genes'.

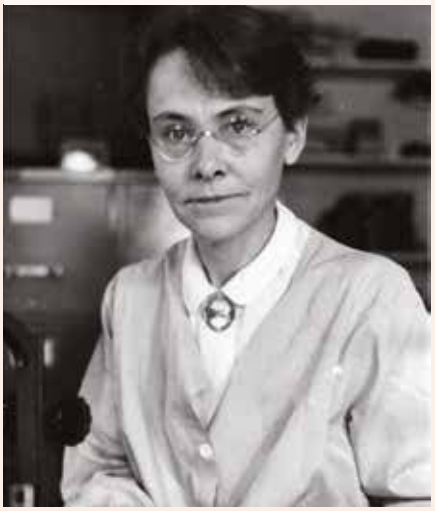

FIGURE 2.127 Barbara McClintock

McClintock contributed to our understanding of the mechanism of crossing over during meiosis and produced the first genetic map for maize. She also linked regions of the chromosome with physical traits and demonstrated the roles of telomeres and centromeres. McClintock also discovered **transposition** and outlined how it could be involved in turning the expression of genes on and off.

Changing scientific paradigms can take time

McClintock pioneered the study of **cytogenetics** in the 1930s. Before the structure of DNA was even discovered, McClintock was the first scientist to outline the basic concept of epigenetics, recognising that genes could be expressed and silenced.

McClintock's theories were revolutionary because they suggested that an organism's genome was not a stationary entity, but something that could be altered and rearranged. This view was highly criticised by the scientific community at the time. She was eventually awarded the Nobel Prize in Physiology or Medicine in 1983, when she was over 80, for research she had done many years before.

Your jumping genes

Some of the repeating sequences within our non-coding DNA are known as **transposons** or 'jumping genes'. They may have originated from invading viruses. These sections have the ability to copy themselves independently of the rest of the genome and then randomly insert themselves in other sections of the genome. Some scientists have suggested that these transposons have shaped our evolution.

transposition the ability of a gene to change position on the chromosome

cytogenetics the study of heredity at a cellular level, focusing on cellular components such as chromosomes

transposons a section of chromosome that moves about the chromosome within a cell through the method of transposition

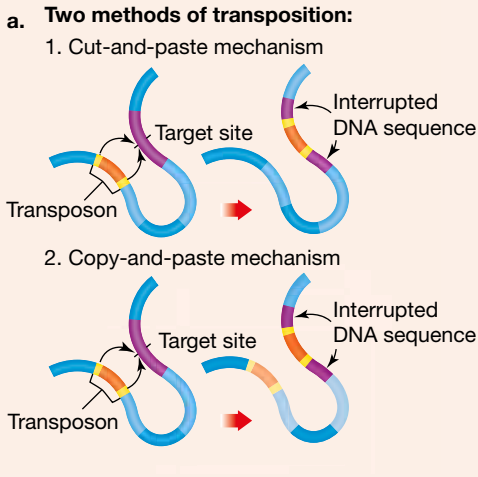

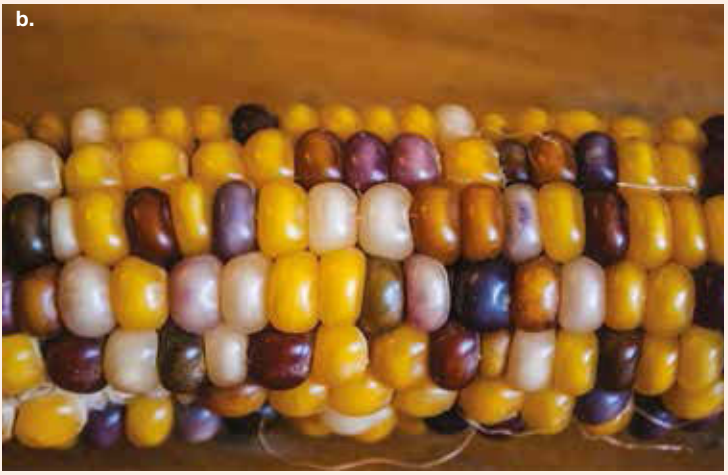

FIGURE 2.128 **a.** DNA sequences known as transposons or 'jumping genes' can copy themselves into other sections of the genome through two different methods. **b.** An example of an corn in which transposons have acted

Australian marsupials and jumping genes

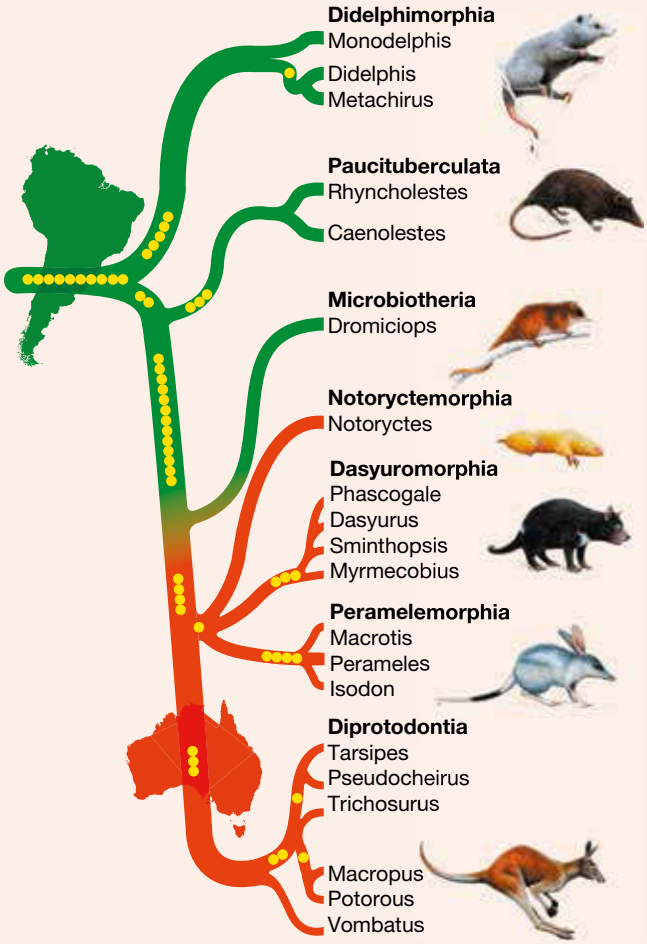

FIGURE 2.129 Jumping genes in marsupials

Scientists have argued about how marsupials such as kangaroos, opossums and Tasmanian devils evolved in South America and Australia. DNA sequencing and the fossil record tell two different stories. Do jumping genes hold the answer to the mystery?

German evolutionary biologist, Maria Nilsson has been investigating this mystery by looking at strange bits of DNA called **retroposons**. Retroposons have the ability to break off chromosomal DNA and then copy and paste themselves elsewhere in the genome. Once they copy and paste themselves, their locations are stable, making them a reliable marker for determining evolutionary relationships.

Nilsson's retroposon data suggest that the Australian and South American marsupials could be divided into two distinct groups that had little contact as they evolved. This supports the DNA sequencing data that they share a single South American ancestor that travelled to Australia before the continents drifted apart, and that they evolved separately afterwards.

retroposons segments of DNA that can break off a chromosome and paste themselves elsewhere in the genome

2.13.4 Our bacterial origins

Much of what we inherit is thought to in fact have a bacterial origin.

The origin of mitochondria and chloroplasts

As well as the genetic material within your nucleus, genetic material is also found within mitochondria in your cells. This is called mitochondrial DNA (mtDNA). Interestingly, mtDNA is circular rather than linear and resembles bacterial DNA rather than eukaryotic DNA, suggested a bacterial origin.

The endosymbiotic theory states that mitochondria (alongside chloroplasts) originated as prokaryotic microbes that had been ingested by an ancestral eukaryotic cell, and not only survived within it but also developed a symbiotic relationship with it.

SCIENCE AS A HUMAN ENDEAVOUR: Our protein assassin

Australian and British scientists have identified the process through which our natural killer cells (part of our immune system) puncture and destroy virus-infected or cancerous cells. A protein called perforin is responsible for forming a pore in the diseased cell. The natural killer cells can then inject toxins into the diseased cell to kill it from within.

By using powerful technologies such as the Australian Synchrotron and cryo-electron microscopy, scientists have determined the structure of perforin and how it creates pores. This protein resembles cellular weaponry used by bacteria, and it is possible that our immune system may have incorporated the genetic information from bacteria within our evolutionary past.

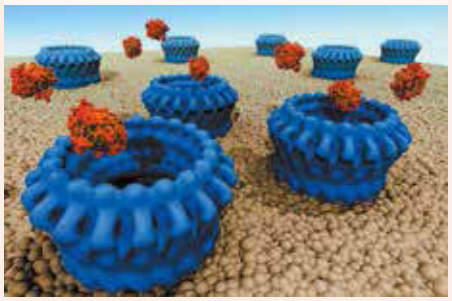

FIGURE 2.130 Where did perforin, our protein assassin, come from?

DISCUSSION

Select one of the following options for discussion with your peers.

a. If it weren't for viruses, ocean ecosystems would stop.
b. How do you feel about the possibility of having viral DNA in your DNA? Construct a PMI chart for a discussion on this question with your peers.
c. Do you think that life (as we know it) could have occurred on planets other than Earth? Justify your response and discuss it with your peers.
d. Do you think that all life on Earth descended from a common origin? Discuss this and justify your opinion.
e. If living things did not share an ancestor that shared ribosomes, ATP and the triplet code, why are these found universally among all living things? Discuss and justify your reasons

on Resources

Weblinks Barbara McClinton Nobel Prize lecture
ENCODE: Encylopedia of DNA Elements

assesson Additional automatically marked question sets

2.13 Exercise

learnON

To answer questions online and to receive **immediate feedback** and **sample responses** for every question, go to your learnON title at www.jacplus.com.au.

Select your pathway

LEVEL 1	LEVEL 2	LEVEL 3
Questions 1, 2, 4	Questions 3, 5, 7, 10	Questions 6, 8, 9, 11

Remember and understand

1. State whether the following statements are true or false. Rewrite any false statements to make them true.
   a. Genetic variation within the holobiont may occur in both the host and the microbial symbiont genomes.
   b. The human genome contains viral DNA.
   c. Human DNA is made up of coding and non-coding sections.
   d. It is possible that our immune system may have incorporated genetic information from bacteria within our evolutionary past.
   e. Some of the repeating sequences within our non-coding DNA are known as transposons or 'jumping genes' and may have originated from invading viruses.
   f. DNA sequences known as transposons have the ability to copy themselves independently of the rest of the genome and then randomly insert themselves in other sections of the genome.
   g. If a viral genome is incorporated into the chromosomes in the host's germline, it does not become a part of the genome of future generations.
   h. Once retroposons copy and paste themselves into the genome, their locations are stable, making them a reliable marker for determining evolutionary relationships.
2. State another name for 'jumping genes'.
3. Provide an example of a retrovirus.
4. Match the term to its description in the following table.

Term	Description
a. Holobiont	A. Organism that lives in a symbiotic relationship
b. Hologenome	B. Close association between two or more organisms of different species, which may benefit one or both members
c. Retroposon	C. DNA sequences that can copy themselves into other sections of the genome
d. Symbiont	D. Piece of DNA that can break off chromosomal DNA and then copy and paste itself elsewhere in the genome
e. Symbiosis	E. The combined genomes of the host and the microbes within it
f. Transposon	F. The host organism and all its symbiont microbiota

Apply and analyse

5. SIS a. State three contributions that Barbara McClintock (1902–1999) made to our scientific understanding.
   b. Describe why McClintock's theories were initially highly criticised by the scientific community and then later considered revolutionary.
6. a. State what the hologenome theory of evolution emphasises.
   b. Outline why we no longer call regions in our DNA that do not code for proteins 'junk' DNA.
   c. Suggest how we know that germline endogenisation has occurred within our human lineage.
   d. Explain how research on retroposons has contributed to our knowledge about the evolution of Australian marsupials.
7. If viruses kill about 20 per cent of all living material in the oceans every day, releasing their contents for other organisms to grow, does that mean that they drive ocean ecosystems? Explain.

8. The genetic code consists of 64 possible triplet DNA combinations that code for one or more of the 20 different natural amino acids; all species on Earth use the same code. Suggest why this might be used as evidence of only one genesis on Earth.

Evaluate and create

9. Given that chance plays a large part in the evolution of life, it is unlikely that life from a very separate origin would have the same biochemistry. Discuss this statement. Do you agree with it? Justify your response.
10. Research one of the following scientific claims and then construct an evidence-based argument that either negates or supports the claim.
    - What was once referred to as 'junk' DNA has played a key role in making us human, because it distinguishes primates from other mammals.
    - What was once referred to as 'junk' DNA in humans is due to the invasion of a million copies of jumping genes.
    - If viruses had not invaded the genomes of our ancestors, mammals as we know them today would not have evolved.
11.

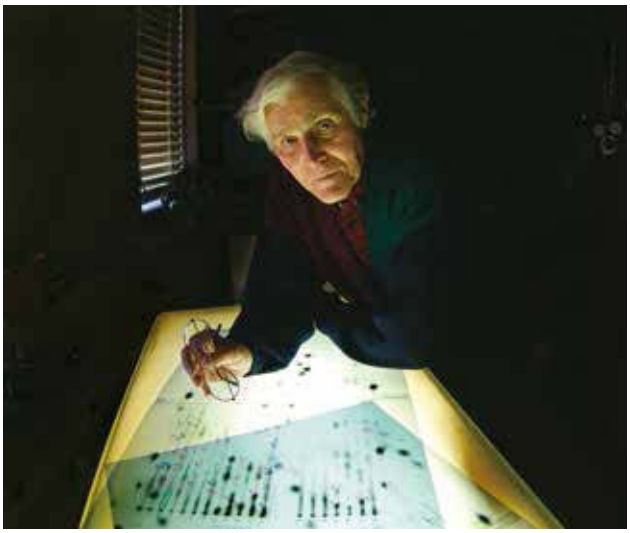

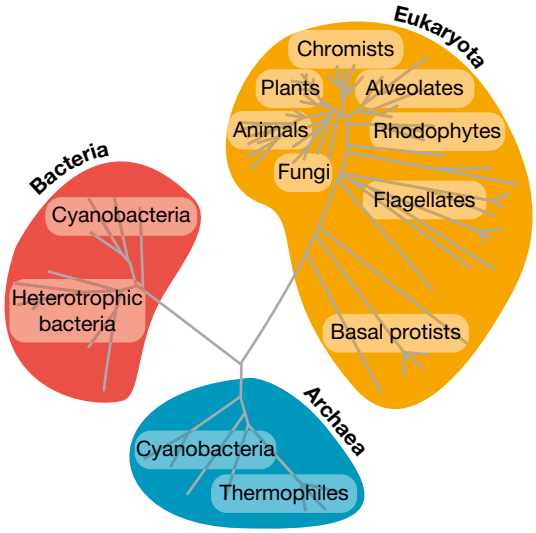

SIS Carl Woese relied on RNA sequences rather than structural features to determine evolutionary relationships among prokaryotes. He discovered that prokaryotes were actually composed of two very different groups: bacteria (cyanobacteria and heterotrophic bacteria) and archaea (halophiles and thermophiles). Due to research by Carl Woese in the 1970s, many scientists now accept that prokaryotes can be divided into two distinct groups and that those in the archaea group are older than bacteria. These ancient ancestors of life on our planet were riddled with viruses. Does that mean that life on Earth originated from viruses? Discuss your thoughts on this theory and find out what evidence allowed for this to be supported.

Fully worked solutions and sample responses are available on your digital formats.

2.14 Thinking tools — Priority grids

2.14.1 Tell me

What is a priority grid?

Priority grids compare two aspects of an idea using two vertical axis. They allow you to discover the best option to follow and why, in turn helping you make decisions and see how views and judgements compare with others.

You can create a priority grid in a few different ways, with some examples shown in figures 2.131 and 2.132.

Priority grids allow you to determine how important different choices are in terms of their impact and the effort required when undertaking them, allowing you to easily see tasks that are quick wins, rewarding yet time-consuming, or thankless (tasks that take time with little impact).

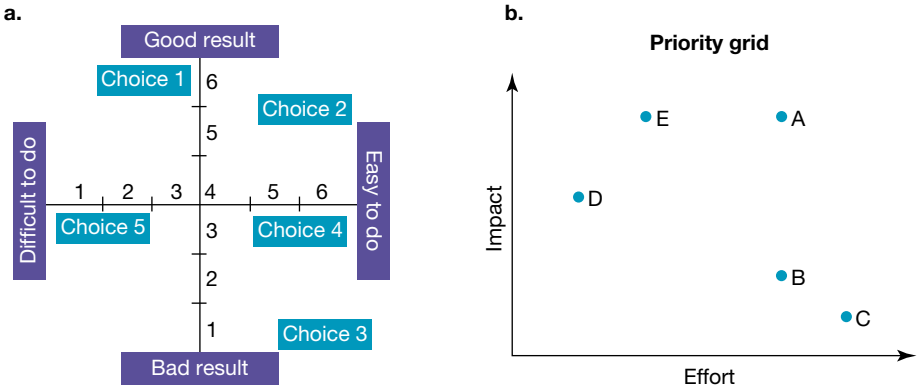

FIGURE 2.131 Two examples of different ways priority grids may be constructed

Why use a priority grid?

Priority grids compare different choices to aspects of the idea, allowing for pros and cons to be easily compared and prioritised. Other comparative types of grids or analyses, such as a SWOT analysis, consider a variety of positive and negative aspects, with a focus on opportunity and threats. This can be useful when examining a specific focus, whereas a priority grid provides a quick insight into different points of focus.

2.14.2 Show me

In order to create a priority grid, you should complete the following.

1. Draw two continuums that cross through each other at right angles (you may wish to split the two lines into equal parts to help guide you).
2. Put a label such as 'Difficult' on the left end of the horizontal scale and one such as 'Easy' on the right end (as shown in figure 2.131a). You might also use a term such as 'Effort' to show this as a continuum (as shown in figure 2.131b).
3. Put a label such as 'High reward' on the top of the vertical scale and one such as 'Low reward' at the bottom of the vertical scale. You might also use a term such as 'Impact' to show this as a continuum.
4. Write a list of choices, activities or tasks appropriate to the topic you are examining.
5. Assess each choice using the two lines, and mark the location where you think it fits, ensuring you label this.
6. Discuss your choices with others and share your ideas, values and judgements, enabling you to make your final priority grid.

Figure 2.132 shows an example of using different types of priority grids when determining who to test for genetic diseases (the letters A to D represent the same variable in each grid).

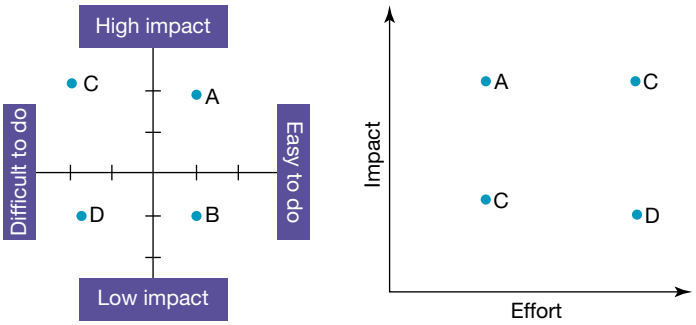

FIGURE 2.132 Using priority grids when determining who to test for genetic diseases

A. Testing at risk individuals where treatment can occur with early intervention
B. Testing at risk individuals where early intervention will not affect the course of a genetic disease
C. Testing every individual for diseases which can be treated with early intervention
D. Testing every individual for all diseases, where early intervention will not affect the course of a genetic disease

2.14.3 Let me do it

2.14 ACTIVITIES

1. In your team, brainstorm statements or choices related to the genetic testing of embryos. Select five of these statements and position them on a priority grid with the following labels.
   Horizontal
   Left side: Difficult decision
   Right side: Easy decision
   Vertical
   Top: Good result
   Bottom: Bad result
2. a. Identify issues related to gene therapy.
   b. Identify different possible uses of gene therapy.
   c. Construct a priority grid to map out different potential uses of gene therapy.
3. Advances in technology may enable us to achieve wonders that were once only accessible in science fiction stories. What do you know about these advances? What benefits and issues can you identify? What is your opinion? Explore these questions by answering the following.
   a. Identify reasons people would want to clone humans.
   b. Research media stories that raise issues related to cloning, particularly of humans. Summarise these issues and identify some implications.
   c. Identify reasons people would want to edit their DNA.
   d. Research scientific technologies that may enable the editing of the human genome (for example, CRISPR).
   e. Outline your opinions on the editing of the human genome using a priority chart.
   f. Share and discuss your opinion with others.

Fully worked solutions and sample responses are available on your digital formats.

2.15 Project — The gene lab

2.15.1 Scenario

Think of how different dog breeds such as chihuahuas, great danes, dachshunds, blue cattle dogs and dobermans are from each other. Yet all of our pet dog breeds — regardless of size, colour, coat and intelligence — are still members of the same species. All dogs are descended from a long-gone species of wolf. Over the thousands of years that they have been humankind's companions, we have selectively bred dogs together so that particular characteristics became more pronounced while others faded out. For example, greyhounds with their long graceful legs were bred for speed while bull-mastiffs were bred for their size and strength. Over time, these characteristics became fixed in that breed. The breeding process is continuous, with new breeds being registered with the International Federation of Dog Breeders every few years.

Dog breeders try to produce dogs that are the ideal examples of their breed, and do so by carefully selecting which dogs to mate. Unfortunately, in their quest to establish these perfect examples, the dogs produced may inherit genetic disorders as a result of unfortunate genetic combinations or inbreeding. Purebred labradors, for example, may develop hip dysplasia, knee problems and eye problems such as progressive retinal atrophy which — as well as preventing the dog from being shown in competitions — have serious effects on the dog's quality and length of life.

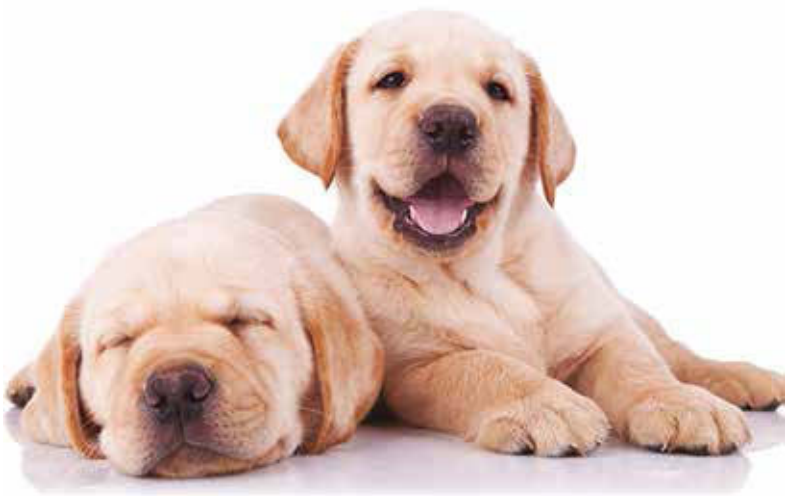

FIGURE 2.133 Understanding genetics is important in dog breeding

Now that genetics and DNA are more fully understood, it is not uncommon for dog breeders to consult with genetic scientists to ensure that the puppies they breed have no disorders.

2.15.2 Your task

You are part of a team of vets that works for the Dog Breeders Association of Australia as genetic counsellors. Your client has a labrador bitch that has a family history of progressive retinal atrophy — a condition that causes gradual blindness. The client would like to breed her to produce for show as many puppies as possible that do not carry the gene for the disorder. The bitch can be mated with three available stud dogs. Given the pedigree of each of these dogs, you must determine which of them should be selected to sire the litter. You will give your recommendations to the client in the form of a genetic report explaining your decision — including family trees, phenotype and genotype identification, and final breeding recommendations.

on Resources

ProjectsPLUS The gene lab (pro-0111)

2.16 Review

Access your topic review eWorkbooks

Topic review Level 1	Topic review Level 2	Topic review Level 3
ewbk-5333	ewbk-5335	ewbk-5337

on Resources

2.16.1 Summary

Chromosomes, genes and DNA, and the history of DNA

- DNA (deoxyribonucleic acid) is a nucleic acid made up of nucleotides.
- Each nucleotide is made up of three parts: sugar (deoxyribose in DNA, ribose in RNA), phosphate and a nitrogenous base (adenine, guanine, cytosine, thymine or uracil).
- DNA has the shape of a double helix made up of two anti-parallel strands of nucleotides, with the outside part of the 'ladder' made up of a sugar–phosphate frame (alternating sugar and phosphate).
- Genes are specific segments of DNA that contain the codes for the production of specific proteins that can result in the expression of particular traits.
- Genes are organised into larger structures called chromosomes, which are located within the nucleus of eukaryotic cells.
- The location of a gene on a specific chromosome is called its locus, whereas genes that are located on the same chromosome are said to be linked.
- Chromosomes can be divided into two main types: autosomes and sex chromosomes (the X and Y chromosomes).

Unlocking the DNA code

- Proteins are made up of amino acids. The instructions for making proteins are coded for in the sequence of nitrogenous bases in DNA.
- RNA is another type of nucleic acid made up of nucleotides. RNA differs from DNA in that it is single stranded, contains ribose instead of deoxyribose, and contains uracil instead of thymine. Messenger RNA (mRNA) and transfer RNA (tRNA) are two types of RNA.
- Three nucleotides in DNA that code for a particular amino acid, or a start or stop instruction, are called a triplet, in mRNA a codon, and in tRNA an anti-codon.
- Transcription is the process of making a complementary mRNA copy of the DNA message to make a protein. mRNA passes through the pores of the nuclear membrane into the cytoplasm to take its genetic copy of the protein instruction message to ribosomes.
- Translation is the process of reading the mRNA message and making the protein it codes for.
- tRNA transfers the appropriate amino acid to its matching code on the mRNA, and then these amino acids are joined together by peptide bonds to make a protein.

Changing the code through mutations

- DNA replication is the process by which DNA makes identical copies of itself.
- Although the process of DNA replication includes checkpoints, sometimes mistakes get through, which can result in a mutation — a change in the DNA.
- In an induced mutation, the cause can be identified; in a spontaneous mutation, it cannot. A factor that triggers mutations in cells is called a mutagen or mutagenic agent.
- Point mutations may be due to the substitution of a nucleotide with a different nucleotide, or the addition or deletion of a nucleotide.

Exploring patterns in the genome and genetic sequences

- The development of automated DNA sequencers has reduced the cost and time required to sequence DNA.
- Gene sequencing identifies the order of nucleotides along a gene.

- A genome is the complete complement of genetic material in a cell or organism. The study of genomes is called genomics. The genome size is often described in terms of the total number of base pairs (or bp).
- The key findings from the Human Genome Project (HGP) were that the human genome has a size of around three billion base pairs (or 3000 Mb) and contains around 20 000 to 25 000 genes, and that all humans share about 99.9 per cent of their DNA.
- Genome maps describe the order of genes and the spacing between them on each chromosome.

Dividing to multiple through cell division

- All cells come from pre-existing cells.
- Mitosis and meiosis are two types of cell division involved in cell production.
- Mitosis is the type of cell division involved in growth, development and repair of tissues. It results in cells that are clones because they are genetically identical to each other and to the original cell.
- Meiosis results in sex cells (or gametes) that contain half the number of chromosomes (haploid). The process of meiosis is a key source of variation due to independent assortment and crossing over of chromosomes.

Passing on genes to the next generation

- The passing on of characteristics from one generation to the next is called inheritance and the study of inheritance is called genetics.
- These alternative forms or expressions of a gene are called alleles.
- The combination of the alleles that you have for a particular gene is called your genotype.
- Your characteristics or features are examples of your phenotype. This is usually determined by both environment and genotype.
- If the allele for a dominant trait is present, it will be expressed. An allele for a dominant trait is denoted with a capital letter.
- The recessive trait is hidden in the presence of the dominant trait and can be expressed only if the allele for the dominant trait is not present. An allele for a recessive trait is denoted with a lower case letter.
- Individuals may be heterozygous and have different alleles at a gene (for example, Bb) or homozygous, and have the same alleles (*BB* or *bb*).
- The term carrier is also used to describe someone who is heterozygous for a particular trait.

Using Punnett squares and pedigrees

- A Punnett square is a diagram that is used to predict the outcome of a genetic cross for each offspring.
- A diagram that shows a family's relationships and how characteristics are passed on from one generation to the next is a pedigree chart.
- Pedigree charts can be used to observe the mode of inheritance, including autosomal dominant, autosomal recessive, X-linked dominant and X-linked recessive.

Genetic testing

- Genetic tests can be used to help identify specific genetic variations within your DNA that may relate to your genetic family relationships or to your health.
- As well as being used to determine gender, genetic tests can be used for the diagnosis, prediction or predisposition to particular genetic diseases or other inherited traits.

Genetic engineering and biotechnology

- Genetic engineering is a type of biotechnology that involves working with DNA, the genetic material located in cells.
- Genetically modified organisms have had their genetic information altered in some way. Transgenic organisms contain a genetic material (such as a gene) from a different species.
- DNA fingerprinting and DNA profiling use variations in the patterns of base sequences in DNA between individuals to identify them.
- CRISPR technology has been developed for genome editing.

2.16.2 Key terms

alleles alternate forms of a gene for a particular characteristic
amino acid an organic compound that forms the building blocks of proteins
amniocentesis a type of prenatal screening in which a sample is collected from the amniotic fluid around a fetus
asexual reproduction reproduction that does not involve fusion of sex cells (gametes)
autosomes non-sex chromosomes
bioinformatics the science of analysing biological data through computers, particularly around genomics and molecular genetics
carrier an individual heterozygous for a characteristic who does not display the recessive trait
cell the smallest unit of life and the building blocks of living things
centromere a section of a chromosome that links sister chromatids
Chargaff's rule a rule that states the pairing of adenine with thymine and cytosine with guanine
chorionic villus sampling (CVS) a type of prenatal screening in which tissue from the chorion is tested during pregnancy
chromatid one identical half of a replicated chromosome
chromosomes tiny thread-like structures inside the nucleus of a cell that contain the DNA that carries genetic information
clones genetically identical copies
codon sequence of three bases in mRNA that codes for a particular amino acid
complementary base pairs in DNA, specific base pairs will form between the nitrogenous bases adenine (A) and thymine (T) and between the bases cytosine (C) and guanine (G)
complete dominance a type of inheritance where traits are either dominant or recessive
cytogenetics the study of heredity at a cellular level, focusing on cellular components such as chromosomes
deoxyribonucleic acid (DNA) a substance found in all living things that contains its genetic information
deoxyribose the sugar in the nucleotides that make up DNA
diploid the possession of two copies of each chromosome in a cell
DNA ligase an enzyme that joins DNA fragments together
DNA replication process that results in DNA making a precise copy of itself
dominant a trait (phenotype) that requires only one allele to be present for its expression in a heterozygote
epigenetics the study of the effect of the environment on the expression of genes
fertilisation penetration of the ovum by a sperm
gametes reproductive or sex cells such as sperm or ova
gel electrophoresis a technique used to separate molecules based on their size through an agarose gel
gene segment of a DNA molecule with a coded set of instructions in its base sequence for a specific protein product; when expressed, may determine the characteristics of an organism
gene therapy altering genes with the intention to treat or prevent disease
genetically modified organism a organism where the genome has been altered
genetic engineering one type of biotechnology that involves working with DNA
genetic engineers scientists who use special tools to cut, join, copy and separate DNA
genetic genealogy the use of DNA along with other genealogical tests to infer relatedness between individuals
genetics study of inheritance
genome the complete set of genes present in a cell or organism
genome maps maps that describe the order and spacing of genes on each chromosome
genomics the study of genomes
genotype genetic instructions (contained in DNA) inherited from parents at a particular gene locus
haploid the possession of one copy of each chromosome in a cell
heterozygous a genotype in which the two alleles are different
holobiont a host and their associated microbiota
hologenome the sum of genetic information of a host and its microbiota
homologous chromosomes with matching centromeres, gene locations, sizes and banding patterns
homozygous a genotype in which the two alleles are identical
homozygous dominant a genotype where both alleles for the dominant trait are present
homozygous recessive a genotype where both alleles for the recessive trait are present
induced mutation a mutation of DNA in which the cause can be identified
inheritance genetic transmission of characteristics from parents to offspring
karyotype an image that orders chromosomes based on their size
kinetochore a region on a chromosome associated with cell division

linkage analysis use of markers to scan the genome and map genes on chromosomes

locus position occupied by a gene on a chromosome

maternal chromosomes chromosomes from the ovum

meiosis cell division process that results in new cells with half the number of chromosomes of the original cell

messenger RNA (mRNA) single-stranded RNA transcribed from a DNA template that then carries the genetic to a ribosome to be translated into a protein

mitosis cell division process that results in new genetically identical cells with the same number of chromosomes as the original cell

molecular genetics study of genetics at a molecular level

monohybrid ratio the 3:1 ratio of a particular characteristic for offspring produced by heterozygous parents, controlled by autosomal complete dominant inheritance

monomers molecules that are the building blocks of larger molecules known as polymers

monosomy a condition where there is only one copy of a particular chromosome instead of two

mutagen agent or factor that can induce or increase the rate of mutations

mutations changes to DNA sequence, at the gene or chromosomal level

nitrogenous base a component of nucleotides that may be one of adenine, thymine, guanine, cytosine or uracil

nucleic acids molecules composed of building blocks called nucleotides, which are linked together in a chain

nucleotides compounds (DNA building blocks) containing a sugar part (deoxyribose or ribose), a phosphate part and a nitrogen-containing base that varies

nucleus roundish structure inside a cell that contains DNA and acts as the control centre for the cell

ova female reproductive cells or eggs

paternal chromosomes chromosomes carried in the sperm

pedigree chart diagram showing the family tree and a particular inherited characteristic for family members

phenotype characteristics or traits expressed by an organism

point mutation a mutation at one particular point in the DNA sequence, such as a substitution or single base deletion or insertion

polymerase chain reaction (PCR) a process which amplifies small amounts of DNA

polymers molecules made of repeating subunits of monomers joined together in long chains

prenatal screening testing a fetus during pregnancy to detect any abnormalities

proteins molecules, such as enzymes, haemoglobin and antibodies made up of amino acids

Punnett square a diagram used to predict the outcome of a genetic cross

recessive a trait (phenotype) that will only be expressed in the absence of the allele for the dominant trait

recombinant DNA a molecule of DNA that contains fragments from more than one source

recombinant DNA technology technology that can form DNA that does not exist naturally, by combining DNA sequences that would not normally occur together

restriction enzymes enzymes that cut DNA at specific base sequences (recognition sites)

restriction fragment length polymorphisms (RFLPs) variations in the lengths of DNA fragments in individuals with different alleles of a gene

retroposons segments of DNA that can break off a chromosome and paste themselves elsewhere in the genome

ribonucleic acid (RNA) a type of nucleic acid that contains ribose sugar

ribose the sugar found in nucleotides of RNA

ribosomal RNA (rRNA) a special type of RNA that forms the structure of ribosomes

ribosome organelle found in the cells of all organisms in which translation occurs

sex chromosomes chromosomes that determine the sex of an organism

sex-linked inheritance an inherited trait coded for by genes located on sex chromosomes

sexual reproduction reproduction that involves the joining together of male and female gametes

single nucleotide polymorphisms (SNPs) genetic differences between individuals that can result from single base changes in their DNA sequences

sister chromatids identical chromatids on a replicated chromosome

somatic cells cells of the body that are not sex cells

sperm male reproductive cell

spontaneous mutation a mutation of DNA that cannot be explained or identified

symbiotic a very close relationship between two organisms of different species

telomerase an enzyme involved in maintaining and repairing a telomere

telomere a cap of DNA on the tip of a chromosome that enables DNA to be replicated safely without losing valuable information

transcription the process by which the genetic message in DNA is copied into a mRNA molecule

transfer RNA (tRNA) molecules located in the cytosol that transport specific amino acids to complementary mRNA codons in the ribosome
transgenic organism an organism with genetic information from another species in its genome
translation the process in which amino acids are joined in a ribosome to form a protein
transposition the ability of a gene to change position on the chromosome
transposons a section of chromosome that moves about the chromosome within a cell through the method of transposition
triplet a sequence of three nucleotides in DNA that can code for an amino acid
trisomy a condition where there are three copies of a particular chromosome instead of two
variation differences between cells or organisms
zygote a cell formed by the fusion of male and female reproductive cells

Resources

Digital document	Key terms glossary (doc-35028)
eWorkbooks	Study checklist (ewbk-5339) Literacy builder (ewbk-5340) Crossword (ewbk-5342) Word search (ewbk-5344)
Practical investigation eLogbook	Topic 2 Practical investigation eLogbook (elog-0689)

2.16 Exercise

learnON

To answer questions online and to receive immediate feedback and sample responses for every question, go to your learnON title at www.jacplus.com.au.

Select your pathway

LEVEL 1	LEVEL 2	LEVEL 3
Questions	Questions	Questions
2, 3, 7, 10, 14	1, 4, 5, 8, 12, 15	6, 9, 11, 13, 16, 17

Remember and understand

1. Identify the whether the following statements are true or false. Rewrite any false statements to make them true.
   a. All nucleotides that make up DNA contain the same type of nitrogenous base.
   b. According to Chargraff's base-pairing rule, adenine binds to cytosine and guanine binds to thymine.
   c. The process of making a complementary mRNA copy of the DNA message is called translation.
   d. Meiosis prevents doubling of the chromosomes at fertilisation because it produces cells with half the chromosome number of the original cell.
   e. The recessive trait can only be expressed if the allele for the dominant trait is not present.
   f. Alleles on chromosomes inherited from each of your parents contribute to your genotype.
   g. Mutations in both germline and somatic cells are passed on to the next generation.
   h. Errors or changes in DNA, genes or chromosomes are called mutations.
   i. Pedigree charts can be used to observe patterns and to predict the inheritance of traits within families.
   j. CRISPR technology has been developed for genome editing.
   k. Gel electrophoresis can be used to separate DNA fragments.
   l. Some of the repeating sequences within our non-coding DNA may have originated from invading viruses.

2. Arrange the sentence fragments provided to complete the sentence that has been started for you.
A living organism _____.
- is made up of
- cells
- DNA
- which contain in the nucleus
- which are made up of
- chromosomes
- which contain
- genes

3. Copy and complete the following figures using the terms provided.
- Homozygous dominant
- Cytosine
- Sugar
- Nitrogenous base
- Adenine
- Phosphate
- Heterozygous
- Thymine
- Homozygous recessive
- Guanine

a.

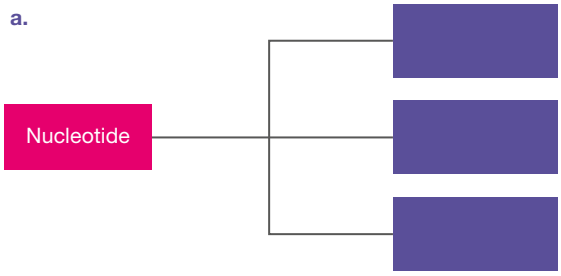

b.

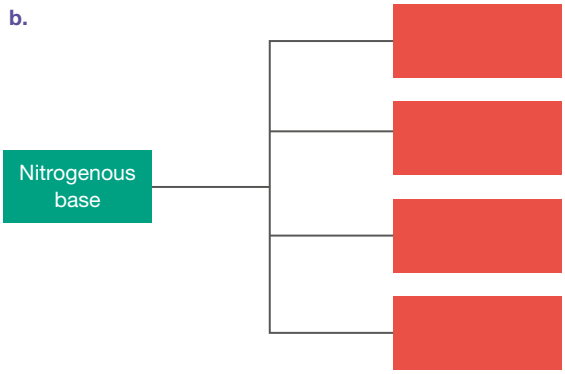

c.

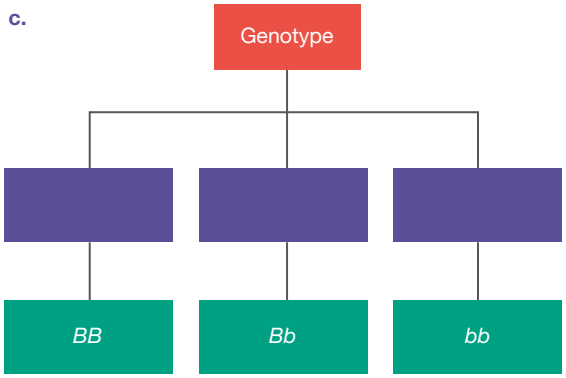

4. Distinguish between the following.
a. Mitosis and meiosis
b. Fertilisation and meiosis
c. Autosomes and sex chromosomes
d. Dominant and recessive

5. Match the term with its description in the following table.

Term	Description
a. Diploid	A. A type of cell division important for growth, repair, and replacement
b. Fertilisation	B. The fusion of gametes
c. Gamete	C. The number of chromosomes in human gametes
d. Haploid	D. The number of chromosomes in normal human somatic cells
e. Meiosis	E. A type of cell division to produce gametes
f. Mitosis	F. Also known as a sex cell
g. Allele	G. Alternative form of a gene
h. Gene	H. Characteristics or features determined by genotype and influenced by environment
i. Genetics	I. Combination of alleles for a particular trait
j. Genotype	J. Segment of DNA that codes for the production of a particular protein
k. Inheritance	K. The branch of science that involves the study of inheritance
l. Phenotype	L. The passing on of characteristics from one generation to the next

6.

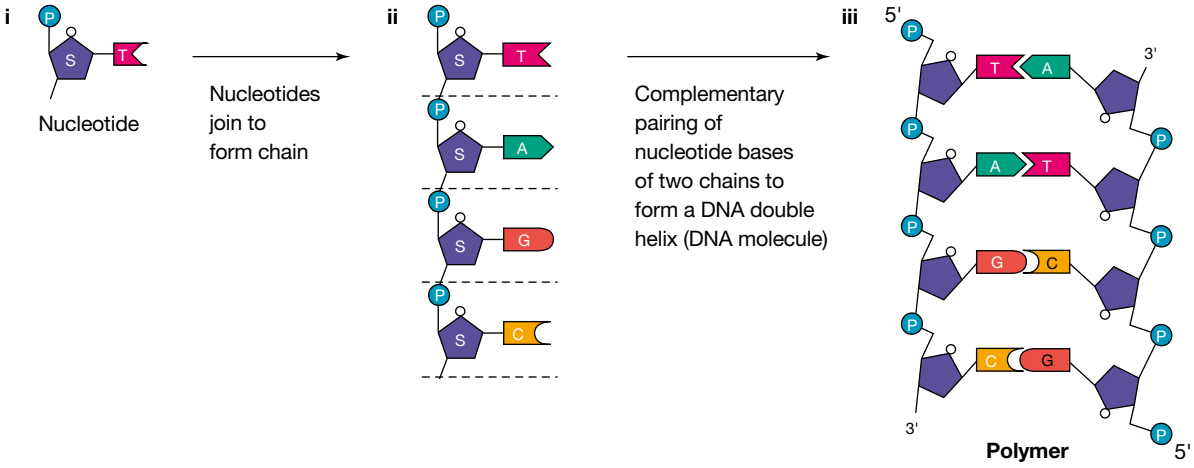

Observe the following figure and use your understanding from this topic to answer the questions.

a. State the name given to a monomer (i) of nucleic acids.
b. If a mistake were made during DNA replication that resulted in thymine being replaced by cytosine in the DNA strand (ii), describe the effect this would have on the structure and function of the double-stranded DNA (iii).
c. State the name of the term used to describe changes in DNA (or chromosomes).
d. Outline two factors that can contribute to causing changes in DNA.
e. Provide an example of a genetic disease that results from a change in the DNA or chromosome.

7.

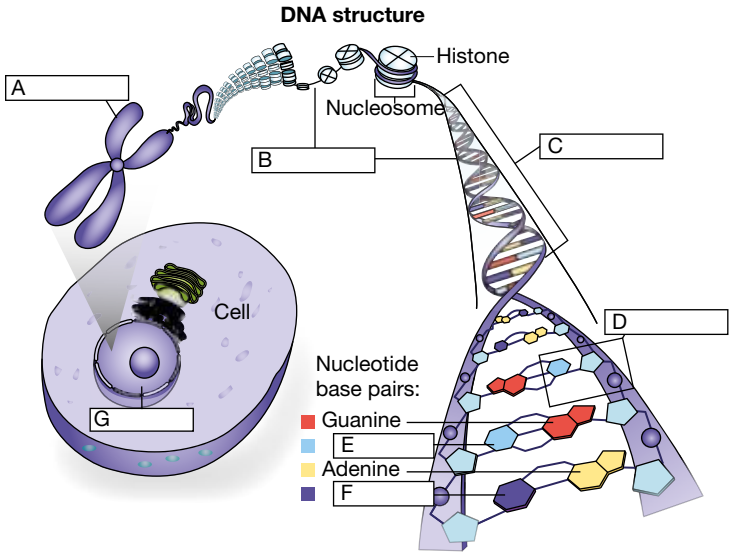

Observe the following figure and use your understanding from this topic to answer the questions.

a. Identify labels for A to F.
b. Describe the relationship between nucleotides, DNA, genes and chromosomes.

Apply and analyse

8. Mitosis and meiosis are both processes involved in the production of new cells.
   a. Outline two differences between these processes.
   b. If an organism has 50 chromosomes, how many chromosomes would you expect in the following.
      i. A cell produced through mitosis
      ii. A cell produced through meiosis
   c. In which of these does crossing-over occur? What occurs during this process?
   d. Summarise the stages of mitosis.

9. Use the mutation mind map provided and your own knowledge from this topic to answer the following questions.
   a. Define the following terms.
      i. Mutation
      ii. Mutagenic agent
   b. State the name of the following.
      i. A physical mutagenic agent
      ii. A chemical mutagenic agent
      iii. Genetic disorder characterised by a change in the number of autosomes
      iv. Genetic disorder characterised by a change in the number of sex chromosomes
      v. Genetic disorder in which a base substitution mutation has occurred
   c. Distinguish between the following.
      i. Induced mutations and spontaneous mutations
      ii. Physical and chemical mutagenic agents
      iii. Base insertion, base substitution and base deletion mutations
   d. Describe what is meant by the following.
      i. A frameshift mutation
      ii. The type of base mutation(s) that can cause it
      iii. The effect that it may have
   e.

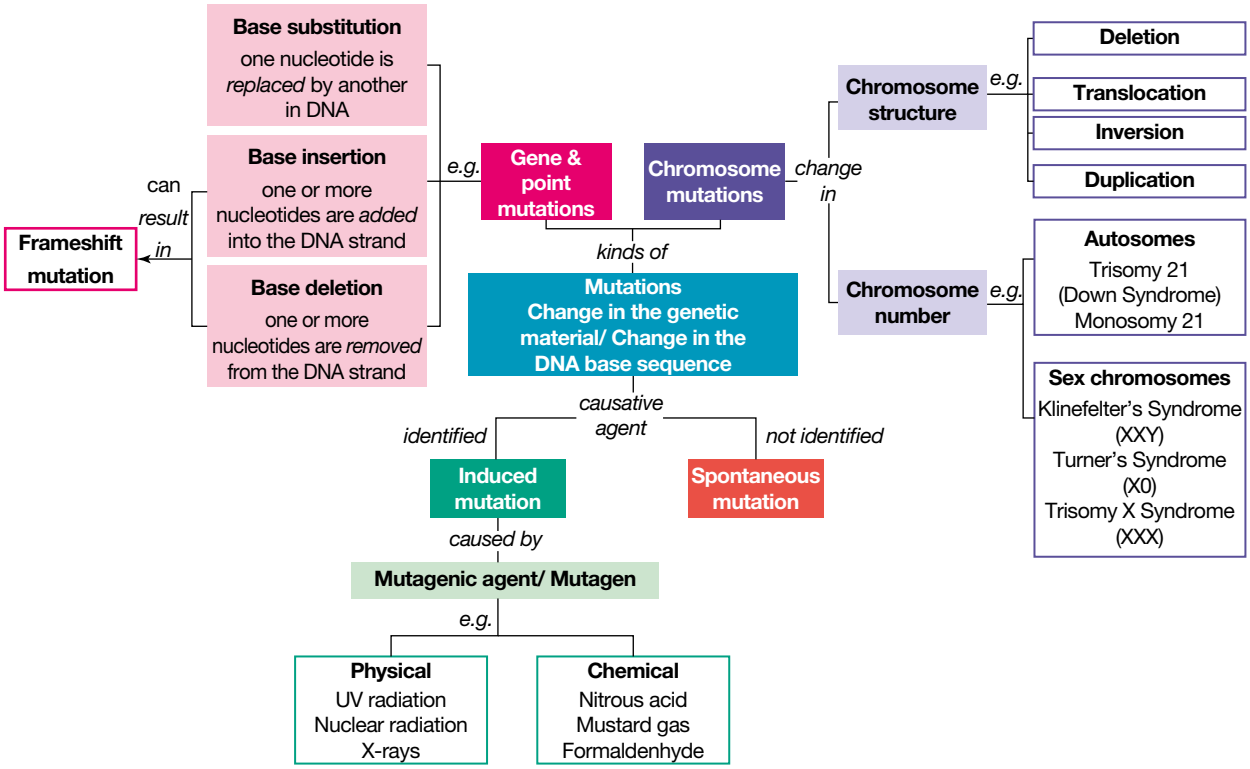

Suggest two more pieces of information that could be incorporated into the mind map on mutation.

10.

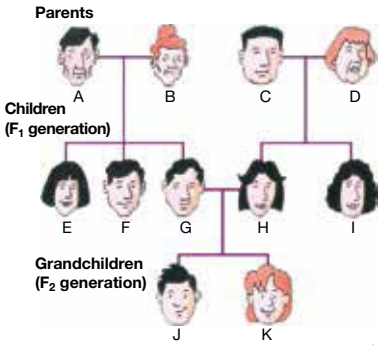

Examine the pedigree chart provided. Let the dark hair allele be represented by *B* and the red hair allele by *b*.
   a. Redraw the pedigree using pedigree symbols and shade all individuals with red hair.
   b. Write the genotypes for the individuals B, G, H and K.
   c. Write the phenotypes for the individuals D and F.
   d. If individuals G and H had another child, what is the chance that it would have red hair?
   e. If individuals F and I had a child, do you think it might be possible for it to have red hair? Explain your reasoning.

11.

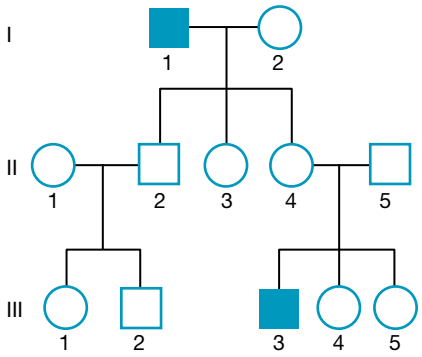

Use the pedigree chart provided, showing inheritance of cystic fibrosis, to determine the following.
    a. Which type of inheritance is responsible for cystic fibrosis? Justify your response.
    b. Is individual II-3 a male or a female? Justify your response.
    c. If *N* = normal and *n* = cystic fibrosis allele, state the genotype and phenotype with respect to cystic fibrosis for the following.
        i. Individual I-1
        ii. Individual I-2
        iii. Individual II-4
        iv. Individual III-3

Cystic fibrosis pedigree

12. Assume that coat colour in mice is inherited by autosomal inheritance and that black coat (*B*) is dominant to white coat (*b*). Use a Punnett square to predict the phenotypes of the offspring of a cross between the following.
    a. A homozygous black mouse with a heterozygous black mouse
    b. A homozygous white mouse with a heterozygous black mouse
    c. Two heterozygous black mice
    d. A homozygous black mouse with a homozygous white mouse
13.

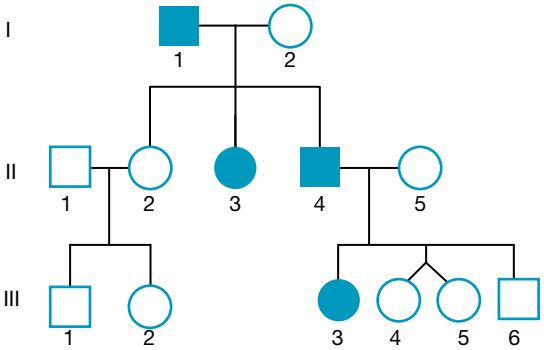

The pedigree chart provided shows the inheritance pattern of Huntington's disease within a family. Huntington's disease is an autosomal dominant trait. Individuals with Huntington's disease are shaded in the provided pedigree chart.
    a. State how many generations are shown.
    b. How many females are in the pedigree?
    c. How many males are in the second generation?
    d. Identify three individuals who have Huntington's disease.
    e. If *H* represents the allele for Huntington's disease, state the genotypes of the following.
        i. Individuals I-1 and I-2
        ii. Individuals II-2 and II-4
    f. Identify the chance that the next child of the following couples will have Huntington's disease. (Use a Punnett square to help you.)
        i. Individuals II-4 and II-5
        ii. Individuals II-1 and II-2
    g. How would the pattern in the pedigree be different for an autosomal recessive trait?

Huntington's disease pedigree

14. Summarise each of the different types of genetic testing and provide a clear example of each.

Evaluate and create

15.

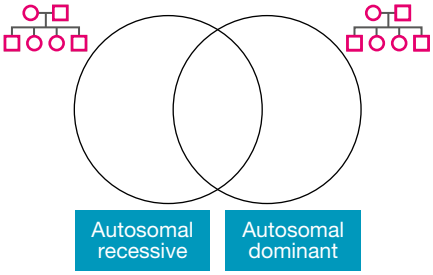

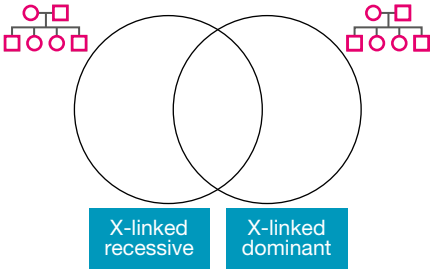

Construct Venn diagrams and add shading to pedigrees like those shown in the following figures to illustrate the similarities and differences between each of the types of inheritance.

16. a.

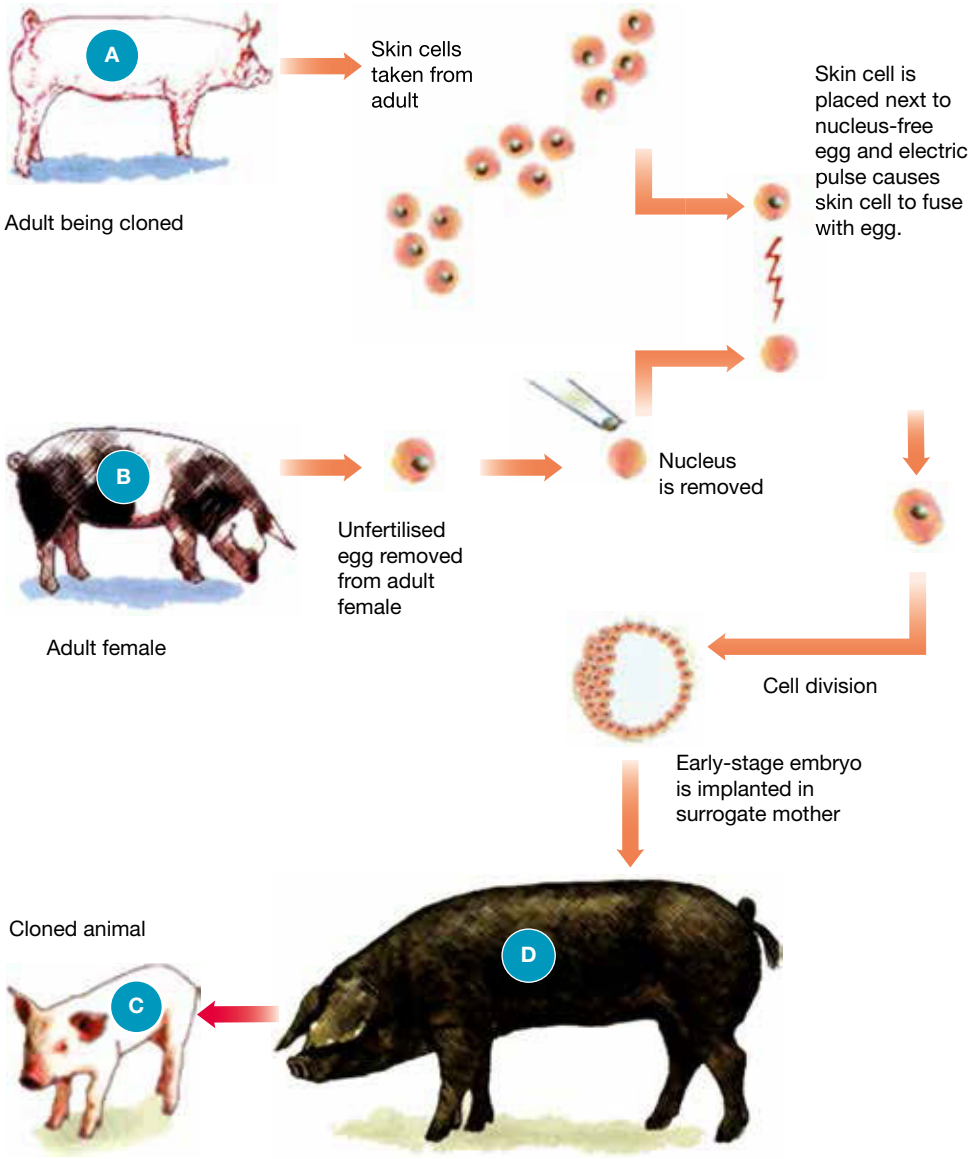

MC Use the following diagram to decide which of the statements is correct.

A. Pig A and pig B are genetically identical.
B. Pig D and pig C are genetically identical.
C. Pig A and pig C are genetically identical.
D. None of the pigs are genetically identical because the environment affects their genotype.

b. Outline ethical implications of this process. Evaluate these implications and state your opinion about the use of this gene technology.

17.

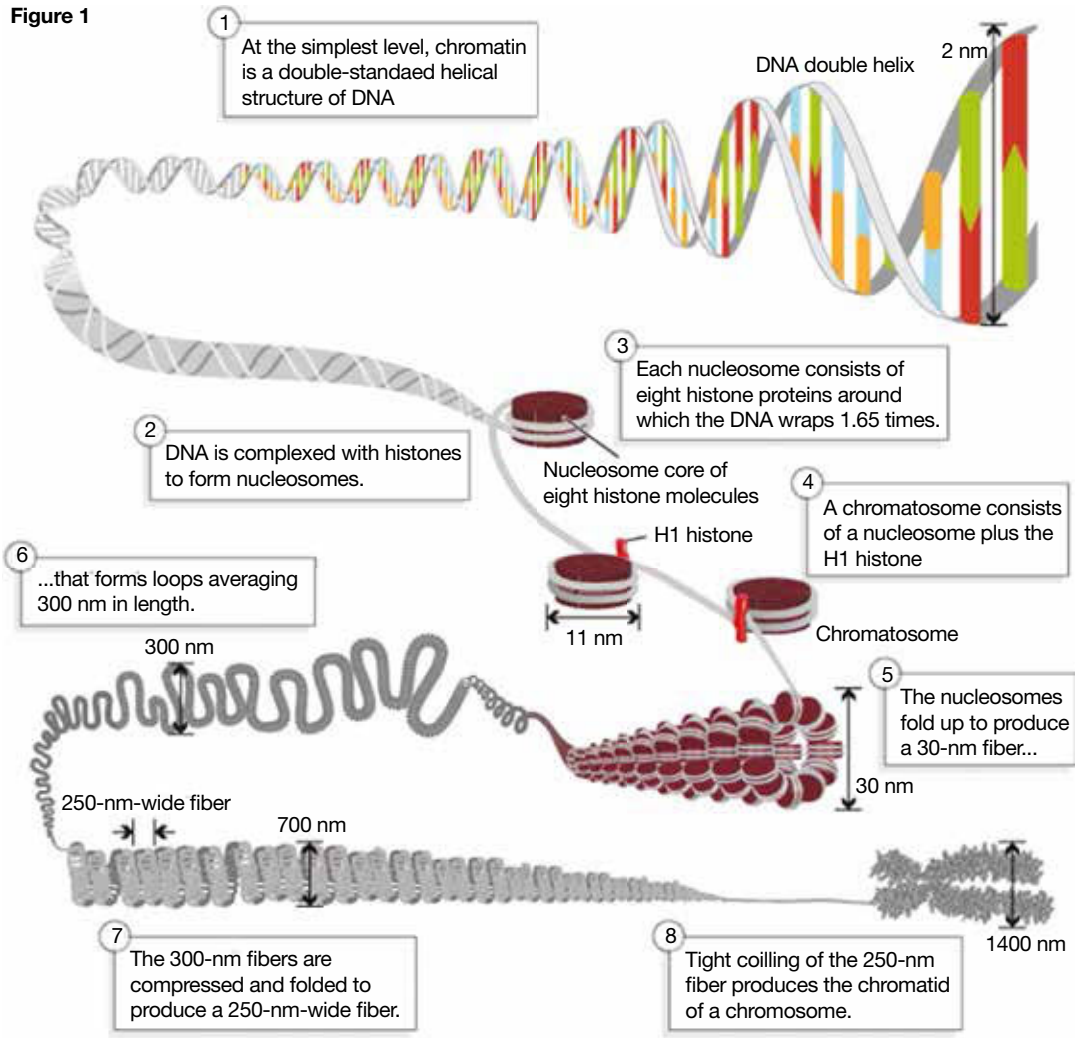

Figure 1

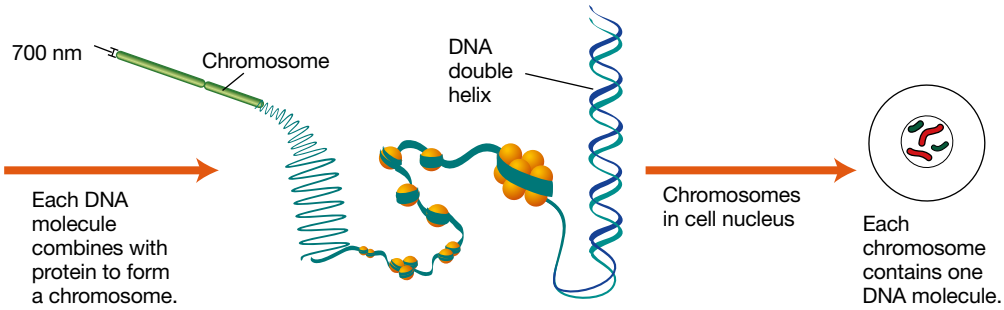

Figure 2

Use the provided figures showing the relationship between DNA and chromosomes and your own knowledge from this topic to answer the questions.

a. State the number of the following.
   i. DNA strands in the double helix
   ii. Molecule(s) of DNA in each chromosome
b. Suggest a reason DNA is wound around histone proteins.
c. Outline the relationship between the following.
   i. DNA, histone proteins and chromosomes
   ii. DNA, genes and chromosomes
d. Suggest why the artist used two different colours to represent the chromosomes in figure 2.
e. Are chromosomes always visible in the nucleus? Explain.
f. Suggest two improvements for each figure.

Fully worked solutions and sample responses are available in your digital formats.

on Resources

eWorkbook Reflection (ewbk-3038)

teachon

Test maker

Create customised assessments from our extensive range of questions, including teacher-quarantined questions. Access the assignments section in learnON to begin creating and assigning assessments to students.

RESOURCE SUMMARY

on Resources

Below is a full list of **rich resources** available online for this topic. These resources are designed to bring ideas to life, to promote deep and lasting learning and to support the different learning needs of each individual.

2.1 Overview

eWorkbooks
- Topic 2 eWorkbook (ewbk-5322)
- Starter activity (ewbk-5324)
- Student learning matrix (ewbk-5326)

Video eLesson
- Epigenetics — switching genes on and off (eles-4210)

Practical investigation eLogbook
- Topic 2 Practical investigation eLogbook (elog-0689)
- Investigation 2.1: Do you fit into your genes or do they fit into you? (elog-0691)

2.2 Chromosomes, genes and DNA

eWorkbooks
- Genes and chromosomes (ewbk-5348)
- Labelling a chromosome (ewbk-5346)

Interactivities
- Cell structures (int-5870)
- Labelling a chromosome (int-8123)

Practical investigation eLogbook
- Investigation 2.2: Extracting DNA (elog-0693)

Weblink
- Karyotype

2.3 Discovering the structure of DNA

eWorkbook
- DNA (ewbk-5352)
- Labelling DNA (ewbk-5350)

Video eLessons
- Rosalind Franklin and Watson and Crick (eles-1782)
- Montage of images of the life and work of Francis Crick and James Watson (eles-4213)
- DNA structure (eles-4166)

Interactivities
- Complementary DNA (int-0133)
- Labelling DNA (int-8124)

Practical investigation eLogbook
- Investigation 2.3: Constructing a model of DNA (elog-0695)

Weblink
- The history of DNA timeline

2.4 Unlocking the DNA code

eWorkbooks
- Protein synthesis (ewbk-5356)
- Labelling the components of protein synthesis (ewbk-5354)

Video eLessons
- Transcription (eles-4167)
- Translation (eles-4168)
- Protein synthesis (eles-4295)

Interactivities
- Transcription (int-8125)
- Translation (int-8126)
- Labelling the components of protein synthesis (int-8127)

2.5 Changing the code through mutations

eWorkbook
- Mutations (ewbk-5358)

Video eLessons
- Polydactyl cat (eles-2698)
- DNA and Hiroshima (eles-1781)
- Types of mutation (eles-4214)

Weblink
- Scientists warn against vitamins

2.6 Exploring patterns in the genome and genetic sequences

Weblinks
- Epigenetic transformation — you are what your grandparents ate
- The Human Genome Project

2.7 Dividing to multiply through cell division

eWorkbooks
- Mitosis (ewbk-5362)
- Labelling the stages of mitosis (ewbk-5360)
- Meiosis (ewbk-5366)
- Labelling the stages of meiosis (ewbk-5364)

Video eLessons
- Amoeba (eles-2694)
- Euglena (eles-2695)
- Stages of mitosis (eles-4215)
- Stages of meiosis (eles-4216)

Interactivities
- Mitosis (int-3027)
- The stages of mitosis (int-3028)
- Labelling the stages of mitosis (int-8128)
- Labelling the stages of meiosis (int-8129)

Practical investigation eLogbook
- Investigation 2.4: Observing cell division (elog-0697)
- Investigation 2.5: What's the chance? (elog-0699)

2.8 Passing on genes to the next generation

eWorkbooks
- Alleles and inheritance (ewbk-5368)
- Mendel's experiments (ewbk-5370)

Video eLessons
- Genotype (eles-4222)
- Phenotype (eles-4223)
- Co-dominance (eles-4224)

Interactivities
- Making families (int-0681)
- Genotype (int-0668)
- Generating the phenotype (int-0178)

Practical investigation eLogbook
- Investigation 2.6: How does the environment affect phenotype? (elog-0701)
- Investigation 2.7: Genetics database (elog-0703)

2.9 Punnett squares and predicting inheritance

eWorkbook
- Practising Punnett squares (ewbk-5372)

Interactivity
- Punnett squares (int-8131)

2.10 Interpreting pedigree charts

eWorkbook
- Pedigrees (ewbk-5327)

Video eLesson
- Autosomal recessive disorders (eles-4221)

Interactivity
- Pedigrees and genotypes (int-8122)

2.11 Exposing your genes through genetic testing

eWorkbook
- Genetic testing (ewbk-5329)

Weblinks
- Cystic fibrosis and carrier screening
- What is genetic counselling?
- Can genetic testing services really predict your future?
- New genetic testing technology for IVF embryos
- DNA chip
- The limits of ancestry DNA tests, explained

2.12 Biotechnological tools to edit the genome

eWorkbook
- Manipulating DNA (ewbk-5331)

Video eLessons
- Sample preparation for DNA electrophoresis (eles-2699)
- DNA amplification (eles-4164)
- Restriction enzymes (eles-4212)
- Ancient resurrection (eles-1070)

Weblinks
- PCR
- Electrophoresis
- Click and clone
- How CRISPR lets us edit DNA — Jennifer Doudna
- What is CRISPR?
- CRISPR in Australia
- What you need to know about CRISPR — Ellen Jorgensen
- Biotechnology timeline

2.13 Interwoven stories of DNA and the genome

Weblinks
- ENCODE: Encylopedia of DNA Elements
- Barbara McClinton Nobel Prize lecture

2.15 Project — The gene lab

ProjectsPLUS
- The gene lab (pro-0111)

2.16 Review

Digital document
- Key terms glossary (doc-35028)

eWorkbooks
- Topic review Level 1 (ewbk-5333)
- Topic review Level 2 (ewbk-5335)
- Topic review Level 3 (ewbk-5337)
- Study checklist (ewbk-5339)
- Literacy builder (ewbk-5340)
- Crossword (ewbk-5342)
- Word search (ewbk-5344)
- Reflection (ewbk-3038)

Practical investigation eLogbook
- Topic 2 Practical investigation eLogbook (elog-0689)

To access these online resources, log on to **www.jacplus.com.au**.

3 Evolution

LEARNING SEQUENCE

3.1 Overview 188
3.2 Classification 192
3.3 Biodiversity and variation 196
3.4 The evolution revolution 206
3.5 Natural selection 213
3.6 Evolution and speciation 221
3.7 Geological time and biogeography 229
3.8 Yesterday's plants 236
3.9 Fossils 239
3.10 More evidence for evolution 249
3.11 Origin of whose species? 256
3.12 Exploring extinction 262
3.13 Tapestries within our biosphere 269
3.14 Thinking tools — Gantt charts 275
3.15 Project — Natural selection board game 277
3.16 Review 278

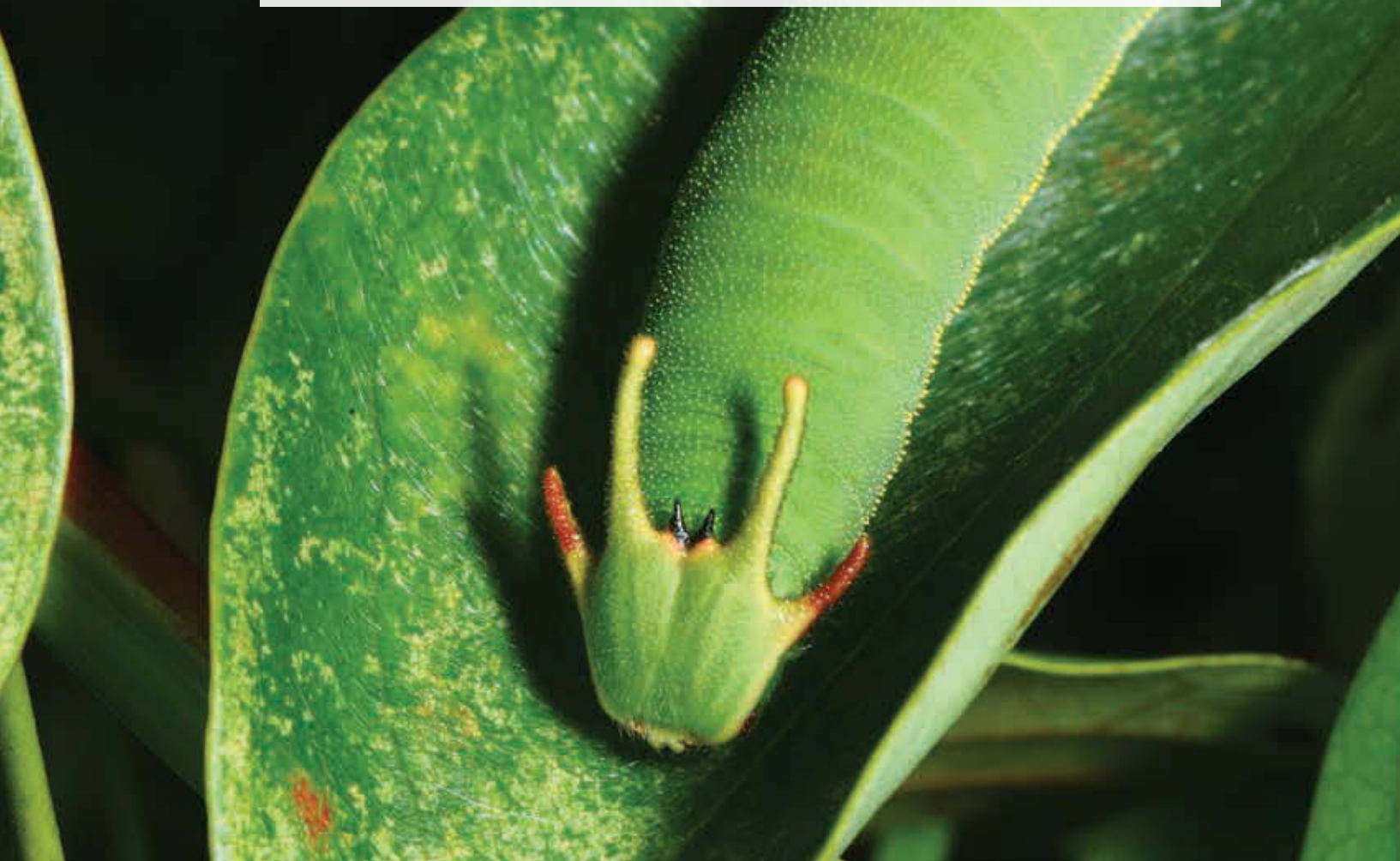

3.1 Overview

Numerous **videos** and **interactivities** are embedded just where you need them, at the point of learning, in your learnON title at www.jacplus.com.au. They will help you to learn the content and concepts covered in this topic.

3.1.1 Introduction

Five minutes to midnight? If we compressed Earth's 4.5-billion-year history into a single year, Earth would have formed on 1 January and the present time would be represented by the stroke of midnight on 31 December. Using this timescale, the first primitive microbial life forms appeared in late March, followed by more complex photosynthetic micro-organisms towards the end of May. Land plants and animals emerged from the seas in mid-November. Dinosaurs arrived early on the morning of 13 December and then disappeared forever in the evening of 25 December. Although human-like creatures appeared in Africa during the evening of 31 December, it was not until about five minutes before the New Year that our species, *Homo sapiens*, appeared on Earth.

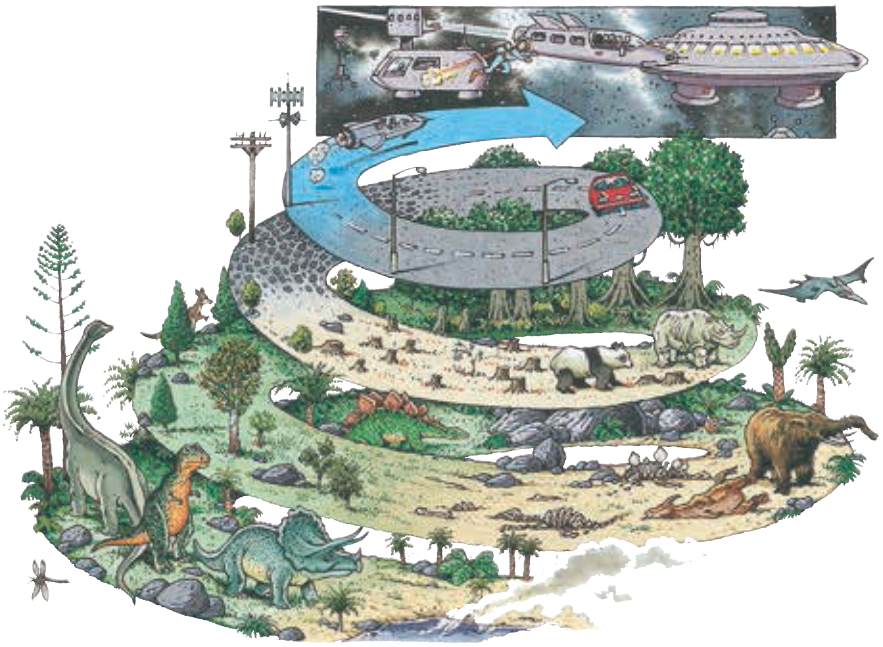

FIGURE 3.1 All environments change over time.

The great diversity of living things may be explained by the theory of evolution by natural selection. Variations upon which natural selection acts may be determined by both genetic and environmental factors. The selection of some variations over others is related to their possible effects on increasing the chances of survival and reproduction of individuals that possess them, such as the caterpillar in the topic opener, who is able to camouflage and hide from predators. In this way, favourable variations may be passed from one generation to the next. But what is the evidence for this theory and how can it be evaluated and interpreted?

on Resources

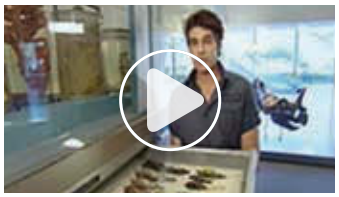

Video eLesson Ancient DNA (eles-1069)

Watch this video to understand how the DNA of ancient and not so ancient humans is analysed at the Australian Centre for Ancient DNA.

3.1.2 Think about evolution

1. Why do humans still have a tailbone despite being born without a tail?
2. What has dating got to do with rocks?
3. How much Neanderthal DNA do you think you have in your genome?
4. How can one species become two?
5. What does a clock have to do with your ancestors?
6. Why should we celebrate our differences?

3.1.3 Science inquiry

Understanding the relatedness between species

When you look at living things around you, have you considered how closely related you are?

Every living thing on Earth is thought to have descended from one single entity. This was a sort of primitive cell that floated around in the primordial soup over three billion years ago. It has been named the last universal common ancestor or LUCA (as shown in figure 3.2). Considerable controversy surrounds this ancestor, because it has left no fossil remains or any other physical clues of its identity. Researchers, however, are comparing genes from all forms of life and have put together a portrait of this cell that could be the ancestor of us all.

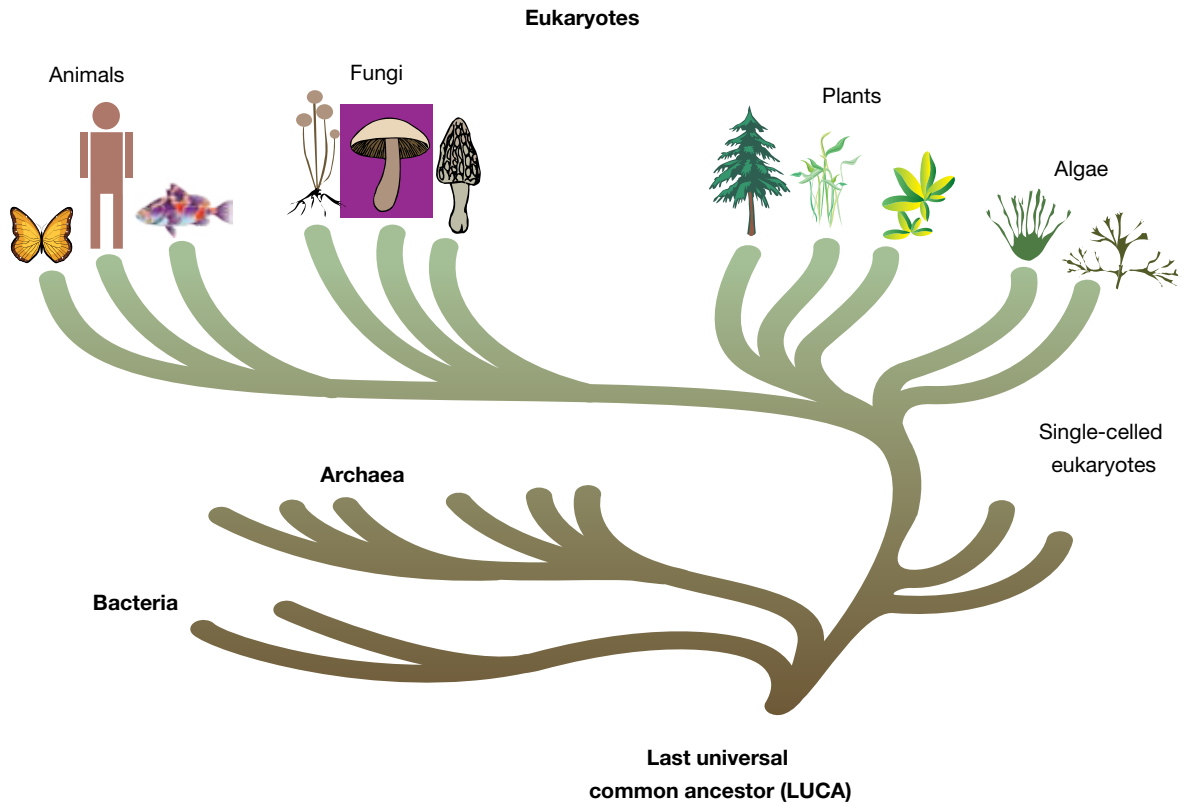

FIGURE 3.2 The theory of the last universal common ancestor

Scientific evidence suggests that LUCA was anaerobic and autotrophic and may have lived in deep iron-sulfur rich hydrothermal sea vents. Advances in technologies over the last couple of decades have enabled scientists to sequence genomes and to produce genome databanks. Interestingly, the expression of some of LUCA's 355 genes may have enabled it to metabolise hydrogen as a source of energy and to tolerate very high temperatures.

elog-0747

INVESTIGATION 3.1

Exploring relatedness and the last universal common ancestor

Aim

To gain an understanding of common ancestors and how features are retained or changed across species

PART A: Investigating similarities in closely related species

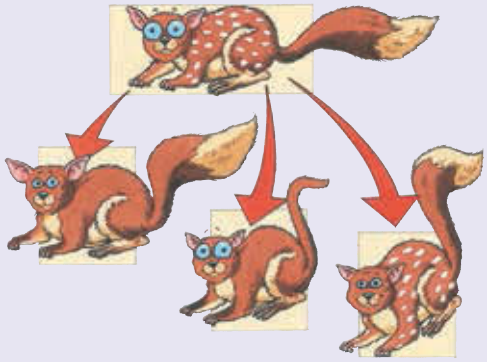

Materials

- Different species of plants

Method

1. Carefully observe the features of the four different species of possums in the figure. Make lists of how the possums are similar and how they are different in your results.
2. Go outside and explore four different species of plant. You may wish to take photos of each. Make lists of how the plants are similar and how they are different in your results.

Results

1. Construct a table outlining ways in which the possums are different and ways in which they are similar.
2. Construct a table outlining ways in which the plants are different and ways in which they are similar.

Discussion

1. Suggest reasons for the differences.
2. Suggest how species may have become different.
3. Would plants and possums have common ancestors? What features do they have in common that may suggest this.

Conclusion

Summarise the differences and similarities between species and why these might be important in evolution.

PART B: LUCA — your ancestor

Method

1. What do you think Earth was like three billion years ago? Find out whether your hypothesis supports current evidence.
2. Suggest the features of organisms that could survive on Earth three billion years ago.
3. Suggest processes or features that may have increased the chance of organisms passing on their traits to their offspring at this time.
4. Design an organism that could survive these conditions.

Results

Provide a labelled diagram of your organism that includes descriptions of all of its features.

Discussion

1. Do any organisms living today share any of these features?
2. Explain why the organism you designed would be able to survive in conditions from three billion years ago.
3. State what LUCA is an abbreviation for and outline why it is important.
4. a. All forms of life are coded by nucleic acids (DNA or RNA). Suggest a reason for this.
   b. Compare your organism with others in your class. What differences would you expect in their DNA and RNA?
5. Based on figure 3.2, identify the following.
   a. Which group branched off the earliest from LUCA?
   b. Are humans more closely related to fungi, plants, algae, bacteria or archaea? Explain how you drew this conclusion.

6. If scientists discovered evidence of a species such as the one you created, how do you think they might show that this is the last universal common ancestor? What processes would they follow to support this?
7. Scientific evidence suggests LUCA possessed the gene necessary to produce the enzyme reverse gyrase. Find out this trait may have enabled LUCA to survive in its harsh environment.
8. Research what is meant by the terms *anerobic* and *autotrophic*. How might these traits relate to LUCA's survival?
9.

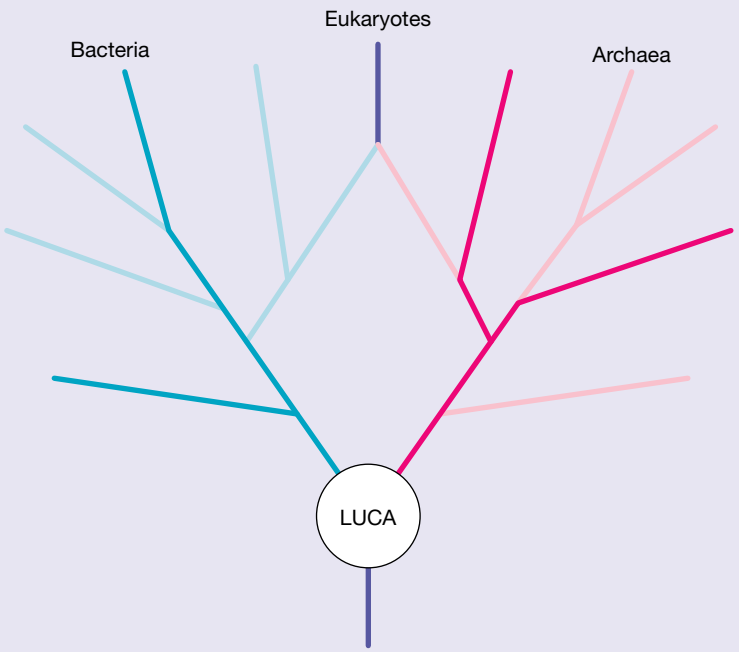

Phylogenetists study the genetic relationships and evolutionary history of organisms. Discoveries from investigations of the historical relatedness of genomes has resulted in some scientists shifting their support for a two-domain phylogenetic tree. In the two-domain tree, scientists hypothesise that eukaryotes evolved from endosymbiosis between archaea and bacteria, as shown in the following figure.

A schematic of the two-domain tree, with eukaryotes evolving from endosymboisis between members of the two original trunks of the tree, archaea and bacteria

Will further advances in technology support this new hypothesis, or will it lead to the synthesis of a new line of thinking?

10. a. Research scientific evidence for and against the two-domain tree hypothesis. Summarise the secondary data you found (include the sources of your information).
    b. Was the research you explored valid and reliable? How do you know?
    c. On the basis of your research, which phylogenetic LUCA tree do you support? Explain.
    d. Discuss your findings and share your views with others.

Conclusion

Summarise what is meant by the last universal common ancestor and what features it might have had to survive in a very different environment from today's.

on Resources

eWorkbooks	Topic 3 eWorkbook (ewbk-6590) Student learning matrix (ewbk-6594) Starter activity (ewbk-6592)
Practical investigation eLogbook	Topic 3 Practical investigation eLogbook (elog-0745)
Weblink	The mysterious origins of life on Earth
learnon	Access and answer an online Pre-test and receive **immediate corrective feedback** and **fully worked solutions** for all questions.

3.2 Classification

LEARNING INTENTION

At the end of this subtopic you will be able to define the term 'species', describe the relationship between classification hierarchy levels, outline the binomial naming system and the five kingdom classification system, and appreciate that classification systems are not fixed.

3.2.1 Classification can change

Classification is not fixed. With the wonders of new knowledge and understanding comes the excitement — and the frustration — of new theories and terminology.

Theories have shifted from a model of two kingdoms (plants and animals), to a five-kingdom model (shown in figure 3.3), and then with several further adjustments, including the introduction of a three-domain system. Initially, the main characteristics used to classify organisms into these groups were structures visible to the human eye — based on features of the organism itself. With the development of microscopes, cell structure was also used. Now, new technologies enable analysis at a molecular level. Such technologies provide details of the chemical composition of organisms (such as DNA sequences) which can also be used to classify them.

As our understanding of the basic structure of organisms (as shown in figure 3.4) has improved, our classification has become more refined over time.

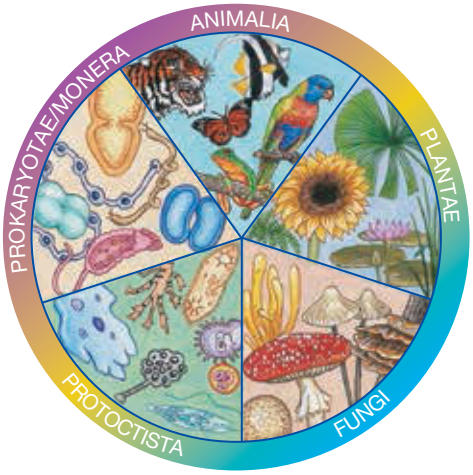

FIGURE 3.3 The five-kingdom model of classification still continues to have variations to this day.

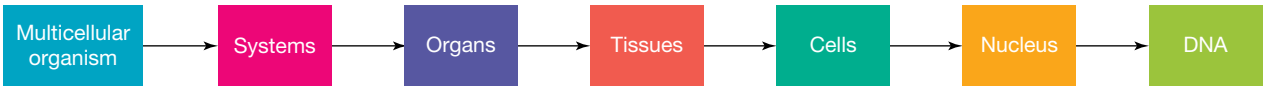

FIGURE 3.4 The basic structure of many living things. Is this the same for all living things?

3.2.2 Changing tides of classification

Robert Whittaker proposed the five-kingdom classification in 1969. In 1990, Carl Woese proposed a model that focused on genetic rather than physical characteristics to divide organisms into groups. This new grouping added broader levels of classification (domains) that were then divided into kingdoms. In 1998, Thomas Cavalier Smith instead proposed two empires and six kingdoms, including a new kingdom, Chromista. He (alongside other researchers such as Michael Ruggiero) refined this again in 2015, adding Archaea back in as a kingdom.

With new technologies, classification systems often change, and are quite flexible over time as new information becomes available. Classification systems have come a long way since the initial division in the 1700s of organisms into Vegetabilia and Animalia!

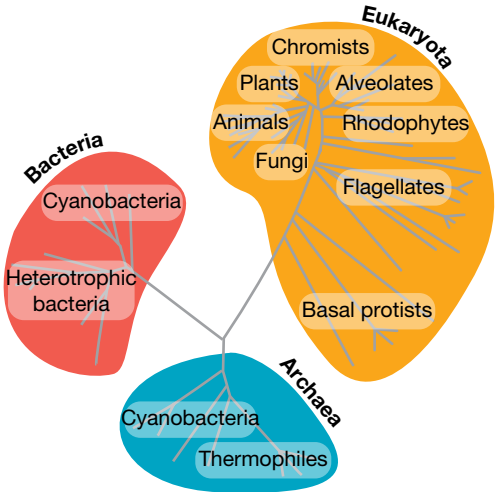

FIGURE 3.5 The organisation of domains and kingdoms in Woese's classification system

Although classification systems are not fixed and can change when new information is discovered, they are particularly useful for categorising organisms into groups. Classification systems help us to see patterns and order, so we can make sense and meaning of the natural world in which we live.

DISCUSSION

With new technologies constantly becoming available, what other types of classification schemes do you think might be suggested? Use the internet to find out the latest classification systems and reasons for their differences from previous systems.

on Resources

Weblink A higher level of classification of all living things

3.2.3 Binomial nomenclature

Classifying organisms into groups provides a framework that uses specific criteria and terminology and improves our communication about organisms. The Swedish naturalist Carolus Linnaeus (also known as Carl von Linné) developed a naming system that could be used for all living organisms. It involved placing them into groupings based on their similarities. He called the smallest grouping **species**.

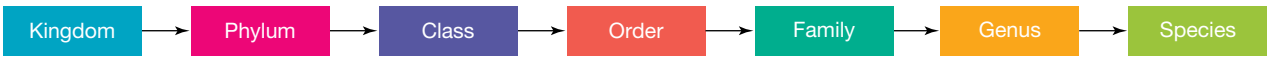

FIGURE 3.6 The naming system from Linnaeus

Linnaeus' naming system was called the **binomial system of nomenclature** because it involved giving each species a particular name made up of two words (The word *binomial* comes from the Latin terms *bi-*, meaning 'two', and *nomen*, meaning 'name'). The scientific names given to organisms were often Latinised. In this system, the species name is made up of a genus name as the first word and a descriptive or specific name as the second word. A capital letter is used for the genus name and lower case for the descriptive name. If handwritten, the species name should be underlined; if typed, it should be in *italics*.

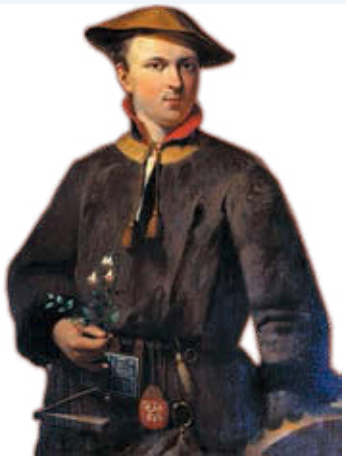

FIGURE 3.7 A painting of Carolus Linnaeus as a young man

species taxonomic unit consisting of organisms capable of mating and producing viable and fertile offspring

binomial system of nomenclature system devised by Carolus Linnaeus giving organisms two names, the genus and another specific name

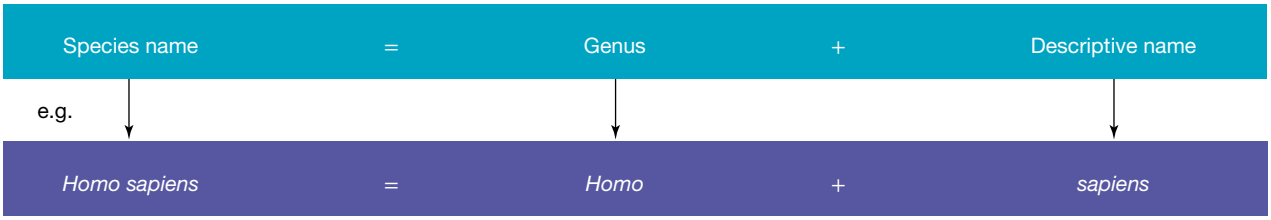

FIGURE 3.8 Naming a species involves using the genus and descriptive name

3.2.4 Species

In the same way that classification schemes have changed, our definition of the term species has also changed.

SCIENCE AS A HUMAN ENDEAVOUR: Historical definitions of species

Historically, the definition of the term *species* has developed and become more refined.

- One of the earliest definitions of species was by John Ray in the late 1600s, who believed that species did not change over time and were able to breed true, believing any variations were accidental rather than definitions of different species.
- In the time of Carolus Linnaeus, a species was a separate group of organisms with shared physical characteristics.
- Jean-Baptiste Lamarck believed that species could in fact change over time, supporting the early ideas of speciation (the creation of new species).
- Charles Darwin, in 1859, appreciated the difficulty in defining a species. He stated that a species was a more arbitrary term, and was a set of individuals that closely represented each other. However, Darwin did appreciate the natural variation within species.
- In 1942, this definition was further refined by Ernest Mayr, who defined species as a group of individuals who were able to interbreed and are reproductively isolated from other groups.

Our current definition of species

Although genetic technologies have blurred the lines of our classification system, our usual definition of species refers to individuals that can interbreed to produce fertile offspring.

Species also fit into another grouping in terms of where they belong within an ecosystem. Ecosystems consist of a number of different communities. Within these communities are **populations** of individual organisms of a species living together in a particular place (habitat) at a particular time.

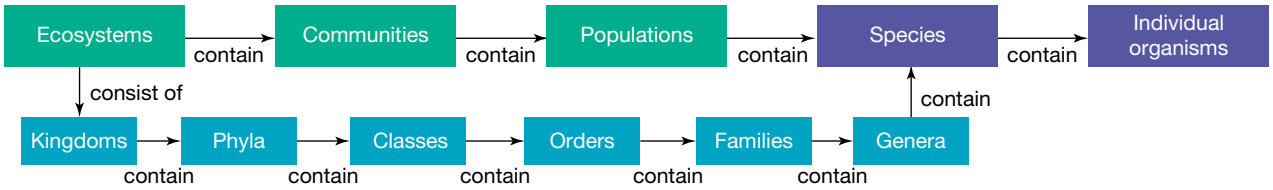

FIGURE 3.9 The interrelationship between ecosystems and species

Understanding what defines a species is vital in understanding **biodiversity**, and how biodiversity within different species is driven by the process of **evolution**.

population members of one species living together in a particular place at the same time

biodiversity total variety of living things on Earth

evolution the process in which traits in species gradually change over successive generations

on Resources

eWorkbook Classification of species (ewbk-6610)

assessON Additional automatically marked question sets

3.2 Exercise

learnON

To answer questions online and to receive **immediate feedback** and **sample responses** for every question, go to your learnON title at www.jacplus.com.au.

Select your pathway

LEVEL 1	LEVEL 2	LEVEL 3
Questions 1, 2, 7, 9	Questions 3, 5, 8, 11	Questions 4, 6, 10, 12

Remember and understand

1. State whether the following statements are true or false. Rewrite any false statements to make them true.
   a. Classification is fixed and does not change.
   b. Classifying organisms into groups provides a framework that uses specific criteria and terminology and improves our communication about organisms.
   c. As you move from kingdoms to species, there are more differences between the members of the group.
   d. Individuals that can interbreed and produce fertile offspring belong to the same species.
   e. Binomial nomenclature involves giving each species a particular name made up of its phylum and its order.
2. Name the three domains that organisms can be categorised into.
3. Match the contributor to their contribution to classification in the following table.

Contributor	Contribution to classification
a. Carl Woese	A. Developed a naming system that could be used for all living organisms and which involved placing them into groupings based on their similarities, with the smallest grouping being called species.
b. Carolus Linneaus	B. Proposed a model that focused on genetic rather than physical characteristics to divide organisms into groups.
c. Robert H. Whittaker	C. Proposed the five-kingdom classification system.

4. a. Define the term 'species'.
   b. Outline the naming system used in the binomial system of nomenclature.
5.

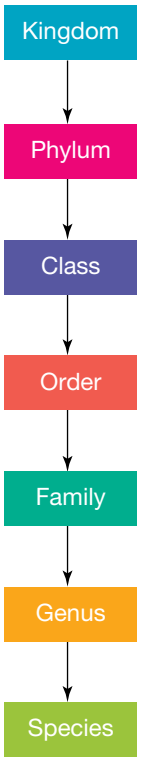

Match the term to its description in the following table.

Term	Description
a. *Homo*	A. Descriptive name
b. *Homo sapiens*	B. Genus
c. *sapiens*	C. Species name

Apply and analyse

6. SIS a. Outline why scientists classify organisms into groups.
   b. Explain why classification of organisms is not fixed.
   c. Explain why the number of kingdoms has changed over time.
   d. Suggest criteria that are used to divide organisms into different kingdoms.
7. Describe the relationships between the two terms in each of the following pairs.
   a. Genus and genera
   b. Phyla and phylum
   c. Homo and sapiens
   d. Genus and species
   e. Species and populations
   f. Species and ecosystems
8. MC Identify which of the following pairs contains members with the most in common and then justify your response.
   A. Kingdom and species
   B. Order and phylum
   C. Genus and family
   D. Class and order

Evaluate and create

9. Create a flowchart using the following terms to show their connections.
   - Populations
   - Ecosystems
   - Tissues
   - Classes
   - Families
   - Genera
   - DNA
   - Organism
   - Species
   - Communities
   - Phyla
   - Nucleus
   - Multicellular
   - Systems
   - Cells
   - Kingdoms
   - Orders
   - Organs
10. Research and report on one of the following contributors to classification. Evaluate how their contributions affected our understanding of classification.
    - Carolus Linnaeus
    - Robert H. Whittaker
    - Carl Woese
11. Research and construct a table showing the key similarities and differences between the three domains.
12. SIS a. Investigate recent research in different kingdoms of living things.
    b. Outline evidence being used to suggest new classifications, or modifications to our current classifications.
    c. State and justify your opinion on whether changes should be made based on the evidence you have outlined.

Fully worked solutions and sample responses are available on your digital formats.

3.3 Biodiversity and variation

LEARNING INTENTION

At the end of this subtopic you will be able to provide examples of biodiversity and variation, describe causes of this and explain their relevance to the survival of a species.

3.3.1 It's great to be different

Look at the dogs in the photograph in figure 3.10. What differences can you see? How did these come about when all the individuals belong to the same species?

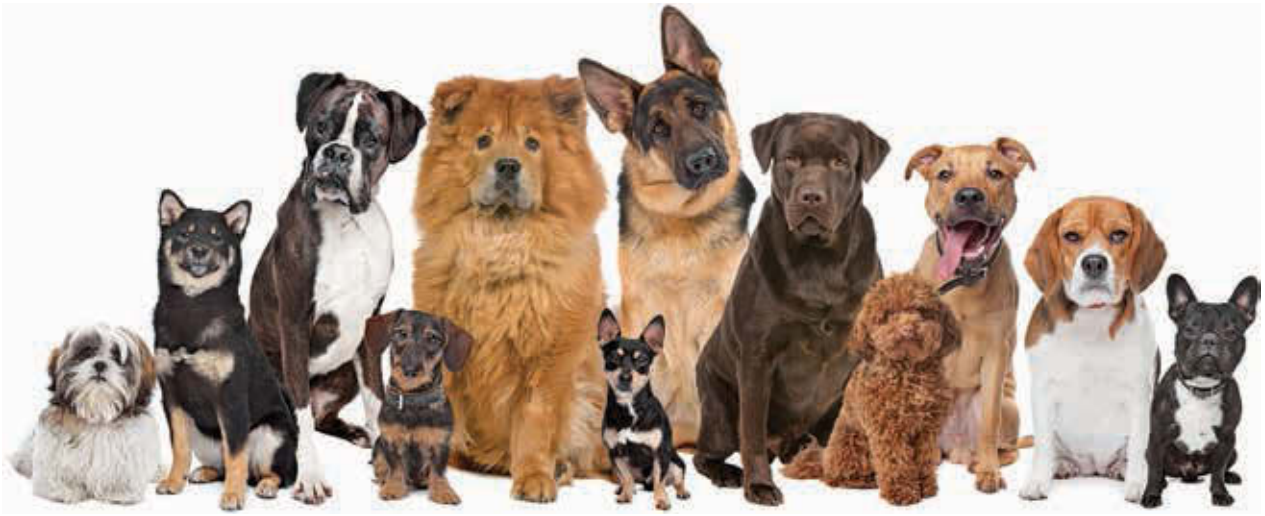

FIGURE 3.10 All these dogs are the same species but have a wide range of variation.

Variation in humans

Have a look at the people around you. How many differences do you notice? How can you explain your observations? One part of your response might deal with genetics and inherited traits; another part might deal with the environment. The **variation** of characteristics or phenotypes within populations has contributed to the survival of our species.

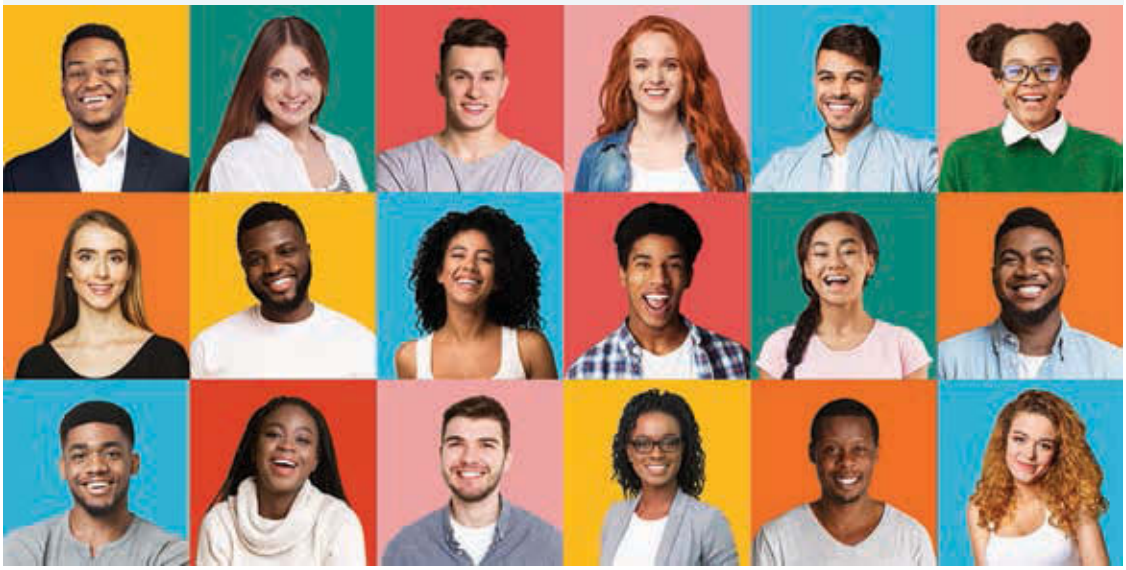

FIGURE 3.11 Lots of variation exists between individuals.

3.3.2 Genetic diversity

Biodiversity (or biological diversity) has to do with variation within living things. Biodiversity can exist on a number of different levels. For example, it can be described in terms of an **ecosystem**, at the level of species, or even at the level of individual genes.

Species diversity is the number of different species within an ecosystem.

In contrast, **genetic diversity** is the range of genetic characteristics within a single species. The most important level in terms of evolution is that of the gene. Variation at a genetic level is an important factor that allows for evolution to occur.

ACTIVITY: Finding variations within a species

Choose a species. Using the internet, magazines or other resources, collect pictures that show variation within the species. Place these on a poster (you may create a physical or digital poster) and label the types of variations.

Causes of genetic diversity

Genetic diversity is important because it codes for variations of phenotypes, some of which may better suit the individual organism to a particular environment than others, giving it an increased chance of survival. If this individual survives, the chance of it reproducing to pass the advantageous gene to its offspring is increased, also giving them an increased chance of surviving. Overall, this genetic advantage will increase the survival of the species within that particular environment. So, how does this genetic diversity come about?

variation differences between cells or organisms

ecosystem community of living things that interact with each other and with the environment in which they live

species diversity the number of different species within an ecosystem

genetic diversity variation in genes between members of the same species

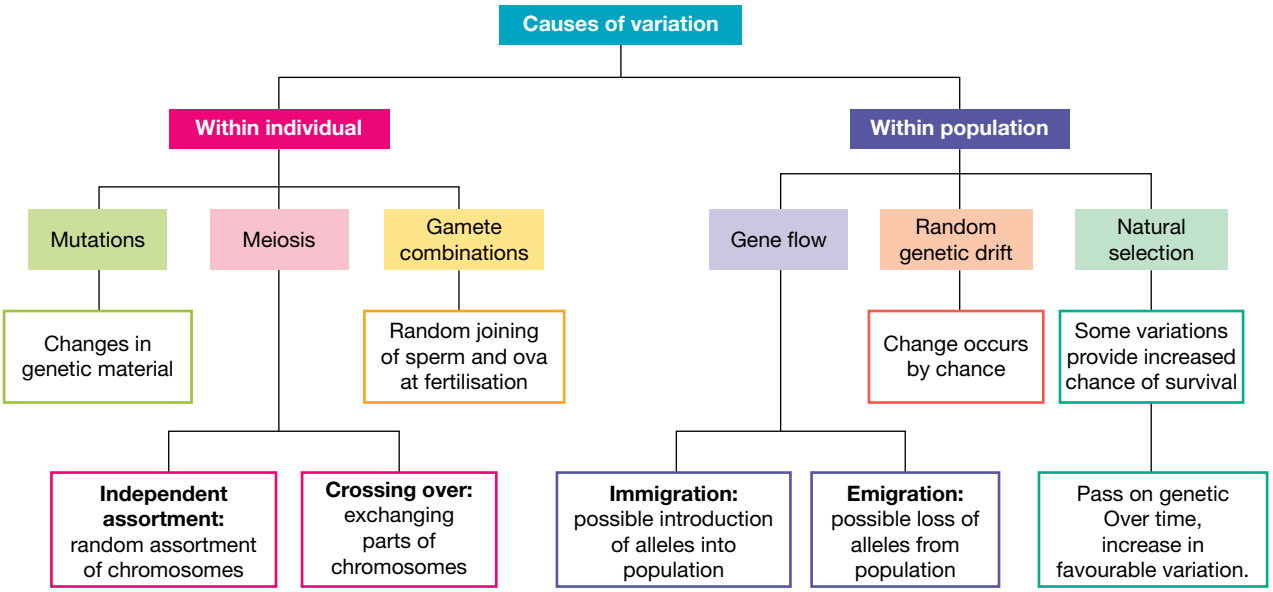

FIGURE 3.12 Causes of variation

3.3.3 Mutation

Mutations can occur in all organisms and is the source of new genetic variation. A change in the genetic code in DNA can lead to a change in the protein that is coded for and produced by that segment of DNA. Examples of mutations were explored in subtopic 2.5. This can change the organism's characteristics.

In figure 3.13, for example, a change in DNA has led to the production of a protein that changes the colour of the mouse from white to black. Mutations that occur in germline cells (such as sperm and eggs) are the source of new alleles (alternative forms of genes) within populations.

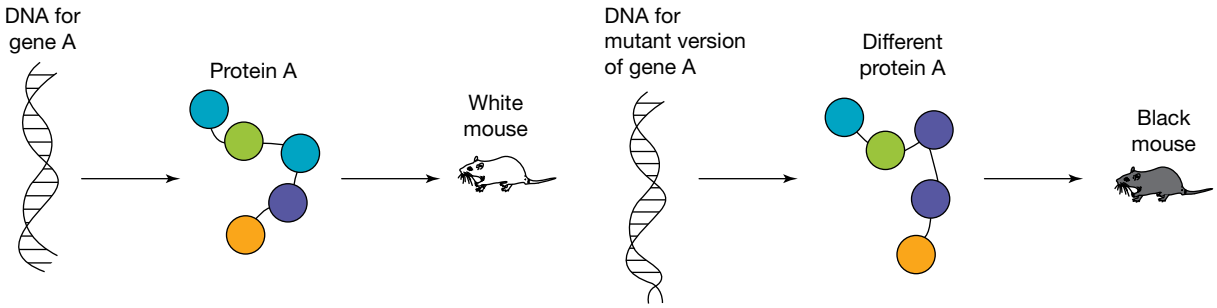

FIGURE 3.13 Differences in DNA and genes can lead to variation between individuals.

Adaptations

Variations that increase chances of survival may lead to new **adaptations**. An adaptation may be considered to be a special feature or characteristic that improves an organism's chance of survival in its environment.

Different types of adaptations are possible; for example:

- structural adaptations (such as hair to keep warm or the colour of a moth)
- behavioural adaptations (such as courtship display to attract a mate)
- physiological adaptations (such as the ability to produce concentrated urine to conserve water).

Can you think of adaptations that you possess that increase your chances of survival in your current environment?

mutation change to DNA sequence, at the gene or chromosomal level

adaptation a feature that aids in the survival of an organism

on Resources

Video eLesson	Blue footed booby mating dance (eles-2701)
Weblink	The five fingers of evolution

3.3.4 Variation between individuals

Variation between individuals that reproduce sexually may also be the result of several other factors besides mutation. Variation between individuals can be described in terms of **alleles** — the alternative forms of genes. These alleles can in turn be passed on to future generations.

Variation can occur during **meiosis** due to:

- the independent assortment of the **chromosomes** into the **gametes** (figure 3.14).
- **crossing over** of sections of maternal and paternal chromosomes (figure 3.15)

These processes were introduced in section 2.7.5 in topic 2.

The combination of gametes that fuse together during fertilisation provides another source of variation, as does the selection of a particular mate.

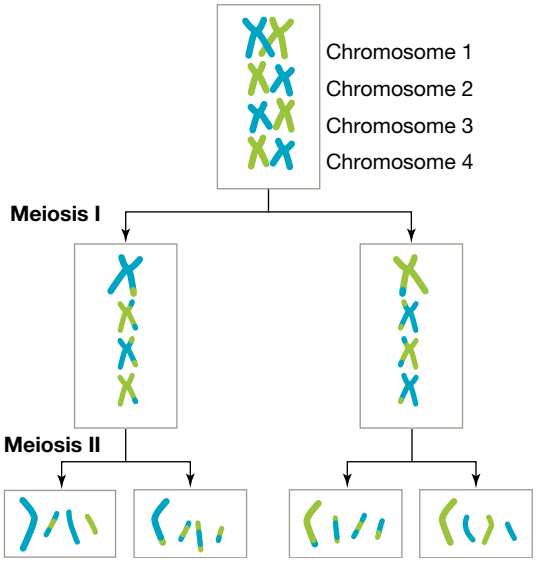

FIGURE 3.14 Independent assortment and crossing over during meiosis are two causes of variation.

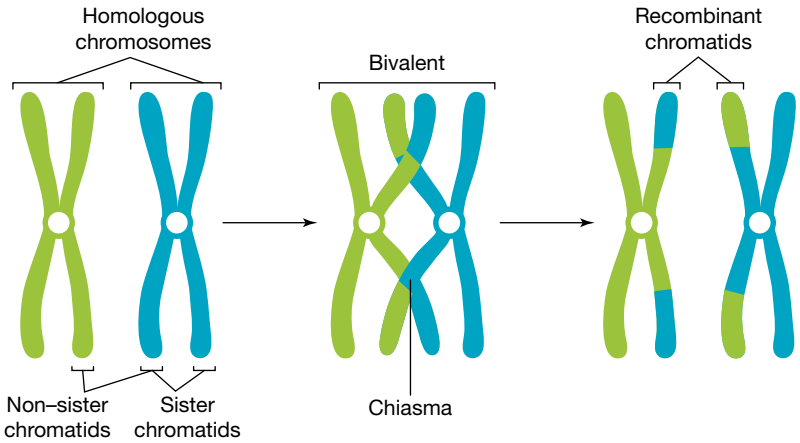

FIGURE 3.15 The process of crossing over

alleles alternative forms of a gene for a particular characteristic

meiosis cell division process that results in new cells with half the number of chromosomes of the original cell

chromosomes tiny thread-like structures inside the nucleus of a cell that contain the DNA that carries genetic information

gametes reproductive or sex cells such as sperm or ova

crossing over exchange of alleles between maternal and paternal chromosomes

ACTIVITY: Modelling variation

Construct a model (using plasticine, pipe cleaners or beads) that shows one of the following.

a. Independent assortment and crossing over

b. Possible variations of outcome from the fertilisation of gametes

3.3.5 Variation within populations

Genetic variation within populations can be referred to in terms of the frequency and number of different alleles within the population. While the genotype describes the combination of alleles for a particular trait within an individual, a **gene pool** describes the alleles for a particular trait within a population.

Within a population, gene mutations, sexual reproduction and **gene flow** may all promote genetic biodiversity or variation within a gene pool. **Genetic drift** (changes due to chance events) and **natural selection** (changes due to some organisms having a survival and reproductive advantage under certain pressures), can also have an impact on allele frequencies — and can result in changes that reduce biodiversity within populations. Natural selection will be explored further in subtopic 3.5.

gene pool the total genetic information of a population, usually expressed in terms of allele frequency

gene flow the movement of individuals and their alleles between populations

genetic drift changes in allele frequency due to chance events such as floods and fires

natural selection process in which organisms better adapted for an environment are more likely to pass on their genes to the next generation

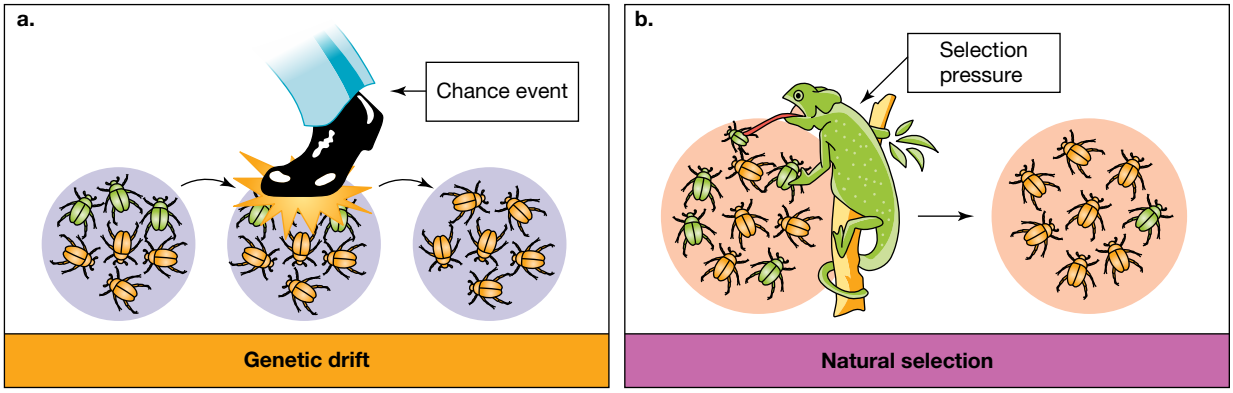

FIGURE 3.16 Examples of genetic drift and natural selection. **a.** In genetic drift, changes in the gene pool are due to chance events (in this case, all beetles had an equal chance of being stepped on). **b.** In natural selection, specific organisms have a trait that gives them an advantage against a certain selective pressure (in this case, orange beetles are more camouflaged).

Source: Bioninja.

CASE STUDY: Frogs and gene pools

When individuals of a species of frog mate, they recombine their genetic material to produce offspring that show a wide variety of characteristics. Such variability within a species is important because it may enhance the chances of survival of the individual's offspring in a changing environment. Some individuals may have genes (or alleles) that assist in their survival. They may then pass these favourable genes on to their offspring. On the other hand, if a large number of frogs emigrated or were removed from a particular habitat without mating, their genes (or alleles) would be removed from the gene pool. Once removed, they are gone forever.

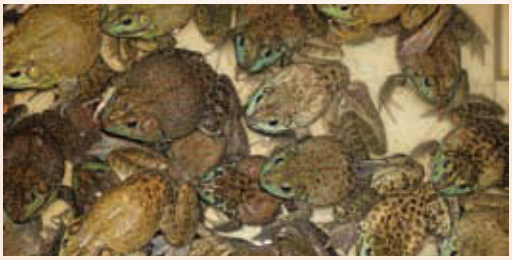

FIGURE 3.17 A species of frog might show a wide variety of characteristics; this variability enhances the chances of survival.

Gene flow

Movement of individuals between populations provides another possible source of diversity. **Emigration** (moving out) may result in the loss of particular alleles; **immigration** (moving in) may result in the addition of new alleles into the population (particularly when the individuals reproduce in the new population).

Before advances in technology provided humans with relatively easy long-distance travel, our species was split into small groups. The separate identities of these groups was maintained by geographical barriers such as mountains and oceans, and by attitudinal and social barriers.

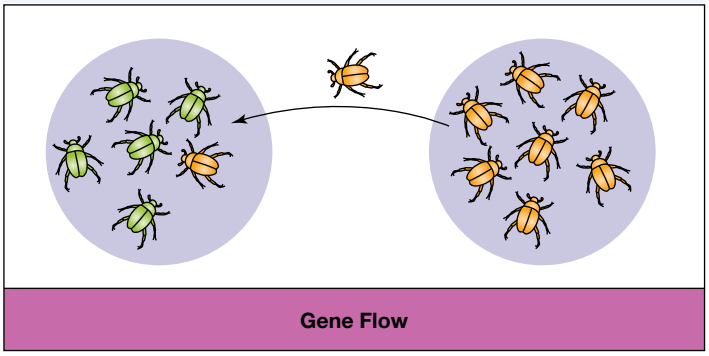

FIGURE 3.18 Gene flow is the movement of individuals.

Source: Bioninja.

With the advent of faster and more accessible means of transport and improved communication technologies, these barriers are now starting to break down, and migration and interbreeding between human groups is widespread.

Sometimes the variation introduced into a population is not beneficial. An inherited anaemic disease, thalassaemia, is common among people living along the Mediterranean coast. As people from this part of the world migrated to Australia, they brought with them the thalassaemia allele. For an individual to have thalassaemia, they need two parents who carry the allele. Therefore, an increasing number of people within the Australian population have this disease.

In other cases, the introduction of a genetic trait into a population may increase the chances of survival of individuals with the trait. This new variation may contribute to increasing the fitness of the population to the current or future environment.

3.3.6 Reduced biodiversity

The use of reproductive technologies such as artificial selection, artificial insemination, IVF and cloning has the potential to unbalance natural levels of biodiversity. These technologies can be used in horticulture, agriculture, and animal breeding to select which particular desired characteristics will be passed on to the next generation.

Artificial selection

For thousands of years, humans have used selective breeding techniques to breed domestic animals and plants. We have selected which animals will mate together based on their possession of particular features, to increase the chances that their offspring will have features that suit our needs. This type of selective breeding is called **artificial selection**.

Because fewer individuals are selected for breeding, genetic diversity is reduced, and inbreeding may result. As well as decreasing variation in the traits of offspring, inbreeding can increase the chances of inherited diseases.

emigration a type of gene flow in which an individual leaves a population

immigration a type of gene flow in which an individual enters a population

artificial selection the process in which humans breed animals or plants in such a way to increase the proportion of desired traits

Artificial insemination

The sperm of a prize-winning racehorse may be used to inseminate many mares, increasing the chance of offspring that also possess the race-winning features of their father. This leads to a larger contribution of alleles from this horse than would naturally be possible. It can also lead to reduced genetic diversity within the populations of horses in which this occurs.

Artificial insemination is also used to impregnate dairy cows. Straws of semen collected from bulls can be tested or kept in liquid nitrogen to be stored for future use.

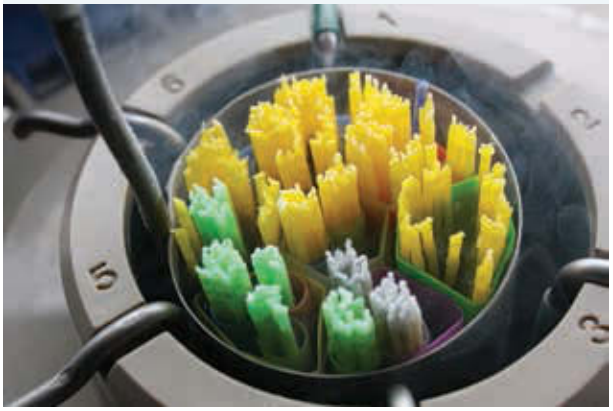

FIGURE 3.19 A liquid nitrogen bank filled with straws of frozen bull semen used for impregnating dairy cows

IVF and embryo screening

In-vitro fertilisation (IVF) techniques allow the testing and selection of embryos for particular characteristics prior to their implantation. This can also have an impact on genetic diversity. Imagine the effect of implanting only female embryos or only those with a particular recessive trait.

DISCUSSION

In small groups, discuss the theoretical implications on human populations if humans were able to allow for the selective implantation of embryos that:

a. are male
b. possess recessive traits such as red hair or blue eyes
c. have a potential for a higher IQ
d. have a potential for paler skin.

Cloning

Imagine the production of a population of genetically identical individuals. Although they may be well suited to a particular environment, what might happen when the environment changes to one that they are not suited to? Cloning can occur in many ways, as outlined in topic 2. (Refer to section 2.13.4 for some examples of this, including information about the cloning of the first mammal, Dolly the sheep.)

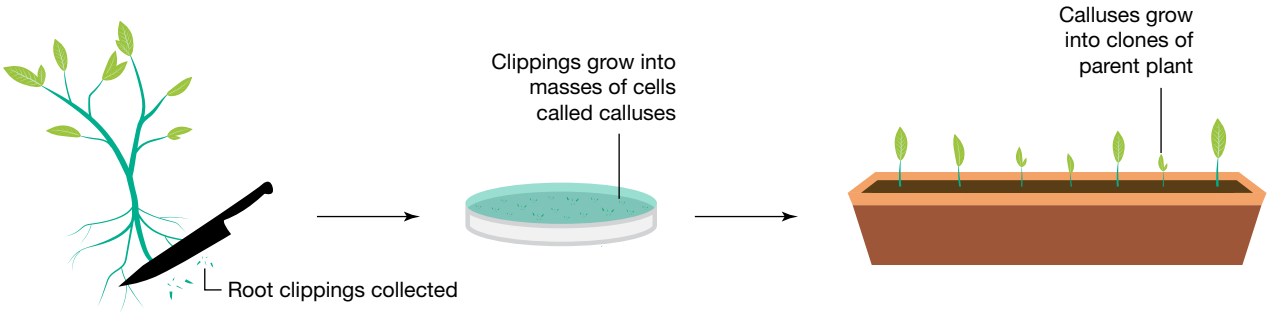

FIGURE 3.20 Cloning in plants

Consequences of reduced biodiversity

Reducing variation in genetic diversity can lead to the eradication of populations or entire species. This is known as **extinction**. If the population or species is exposed to an environmental change or threat (for example, disease, climate change or lack of a particular resource), the reduced variation may mean that there is less chance that some of the species will survive to reproduce.

extinction complete loss of a species when the last organism of the species dies

on Resources

eWorkbook	Variation, biodiversity and adaptations (ewbk-6612)
assesson	Additional automatically marked question sets

3.3 Exercise

learnon

To answer questions online and to receive **immediate feedback** and **sample responses** for every question, go to your learnON title at www.jacplus.com.au.

Select your pathway

LEVEL 1	LEVEL 2	LEVEL 3
Questions	Questions	Questions
1, 4, 6, 9, 11	2, 3, 7, 10, 13	5, 8, 10, 12, 14, 15

Remember and understand

1. State whether the following statements are true or false. Rewrite any false statements to make them true.
   a. Biodiversity (or biological diversity) has to do with variation within living things.
   b. The similarity of characteristics or phenotypes within populations has contributed to the survival of our species.
   c. The use of reproductive technologies such as artificial selection, artificial insemination, IVF and cloning have the potential to select which particular characteristics will be passed on to the next generation, and hence may result in reduced biodiversity.
   d. In artificial selection, because fewer individuals are selected for breeding, genetic diversity is increased.
   e. Inbreeding may result in increased variation in traits of offspring and decreased chances of inherited diseases.
   f. Reduced variation in genetic diversity increases the chances of survival of the species.
2. Match the type of diversity to its description in the following table.

Type of diversity	Description
a. Biodiversity	A. Diversity in ecosystems
b. Ecosystem diversity	B. Range of genetic characteristics within a single species
c. Genetic diversity	C. The number of different species within an ecosystem
d. Species diversity	D. Total variety of living things on Earth, their genes and the ecosystems in which they live

3. Select the appropriate word to complete the following sentences.
   - meiosis
   - protein
   - sperm
   - independent assortment
   - phenotypes
   - alleles
   - sex
   - crossing over
   - DNA
   - increasing

   a. Genetic diversity is important because it codes for variations of _____, some of which may better suit the individual organisms to a particular environment than others, _____ its chances of survival.
   b. A change in the genetic code in _____ can lead to a change in the _____ that is coded for and produced by that segment of DNA, which can change the organism's characteristics.
   c. Mutations that occur in _____ cells (such as _____ and eggs) are the source of new _____ (alternative forms of genes) within population.
   d. Variation between individuals that reproduce sexually can also occur during _____ due to _____ of sections of maternal and paternal chromosomes, and also due to the _____ of the chromosomes into gametes.
4. Match the cause of variation within populations with its description in the following table.

Cause of variation	Description
a. Emigration	A. Change in variation that occurs by chance
b. Gene flow	B. Individuals move in to population — possible gain of alleles into population
c. Immigration	C. Individuals move out of population — possible loss of alleles from population
d. Natural selection	D. Movement of individuals between (in or out) of populations
e. Random genetic drift	E. Where some variations provide individuals with increased chances of survival so they survive and pass genetic information on to offspring, meaning over time, the number of those in population with the favourable variation increases

5. Identify the type of adaptation ((i) behavioural adaptation, (ii) physiological adaptation or (iii) structural adaptation) for each of the following examples.
   a. Hair to keep warm
   b.

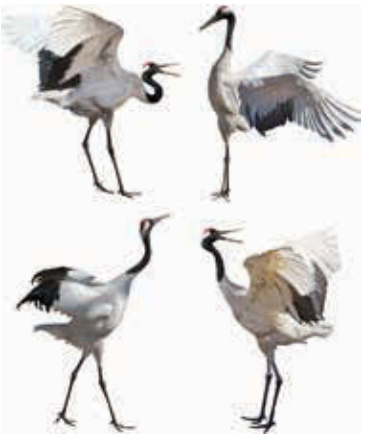

Courtship display to attract a mate (as pictured)
   c. Ability to produce concentrated urine to conserve water

Apply and analyse

6. a. Explain why genetic diversity is important to the survival of a species.
   b. Predict what will happen if a species does not possess the genes that allow it to adapt to new environmental conditions.
7. Describe and provide examples of sources of genetic variation for the following.
   a. An individual
   b. A population
8. a. Outline the relationship between mutation and genetic variation.
   b. Explain why mutations are important to asexually reproducing organisms.
   c. Are all mutations bad? Justify your response.
9. Distinguish between the following pairs of terms.
   a. Genetic diversity and species diversity
   b. Immigration and emigration
   c. Alleles and the gene pool
10. a. Describe how IVF and related technologies could reduce human genetic diversity.
    b. Discuss the advantages and disadvantages of artificial insemination.

Evaluate and create

11. a. Describe the role of meiosis in generating genetic variation.
    b. Draw a diagram or create a model to summarise this.
12. a. Describe how humans have achieved artificial selection. Outline two clear examples.
    b. State the desired outcome of artificial selection.
    c. Predict possible consequences of artificial selection on genetic diversity. Justify your response.

13.

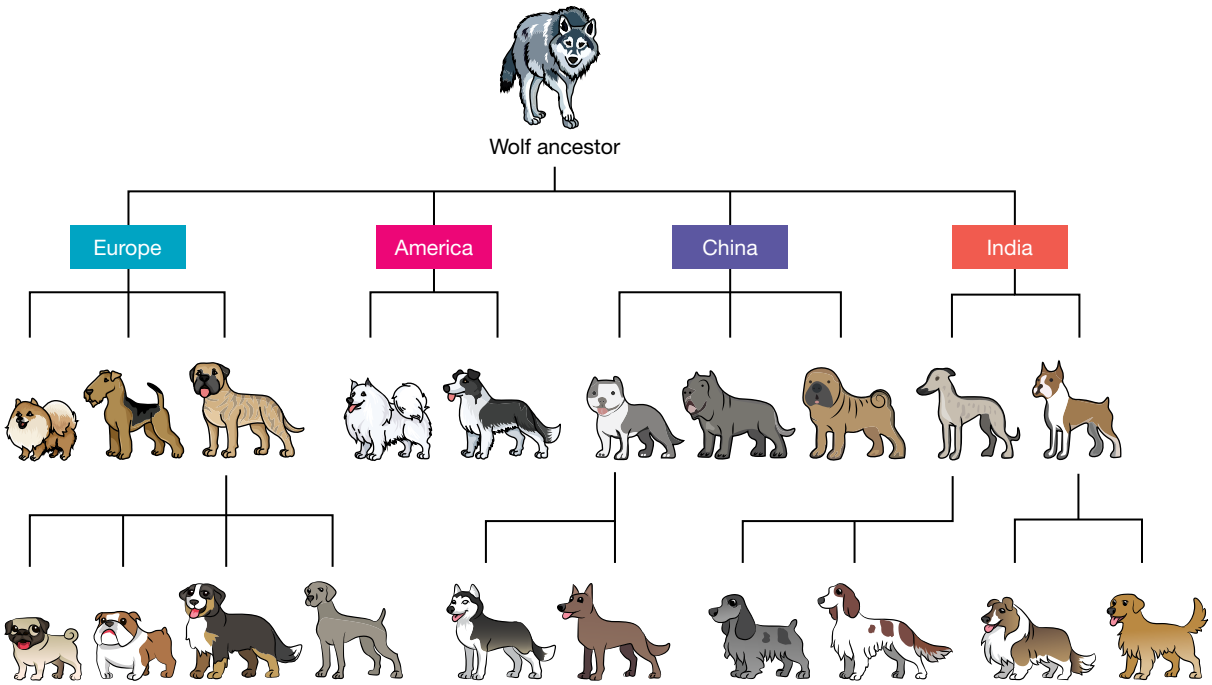

SIS a. List the differences you can see among different breeds of dogs.
   b. Explain how these variations likely came about.
   c. Find out more about artificial selection in dogs and how it is currently used in Australia. Construct a graph to display your findings.

Source: Bioninja.

14.

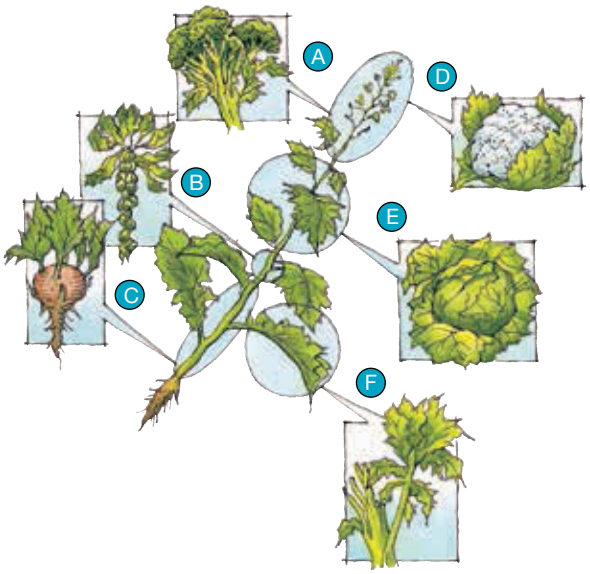

Brassica oleracea is a common ancestor to a number of vegetables.

A Broccoli (inflorescence) (*Brassica oleracea* var. *cymosa*)

B Brussels sprouts (lateral buds) (*Brassica oleracea* var. *gemmifera*)

C Kohlrabi (stem) (*Brassica oleracea* var. *gonglyoides*)

D Cauliflower (flower) (*Brassica oleracea* var. *botrytis*)

E Cabbage (terminal buds) (*Brassica oleracea* var. *capitata*)

F Kale (leaf) (*Brassica oleracea* var. *acephala*)

   a. Identify differences between *Brassica oleracea* and each of the species in the figure shown.
   b. Explain how these differences came about.
   c. All of these vegetables were produced by artificial selection and share a common ancestor. Could this have happened by natural selection also? Justify your response.

15. SIS Read the article and answer the following questions.

Bacteria don't sunbake!

The ozone layer helps to filter out many harmful UV rays. In Precambrian times, over 540 million years ago, there was, however, no ozone layer. How then did life survive? To answer this question, a team of biologists from NASA's Ames Research Centre in California has been studying microbial mats of bacteria and blue–green algae, the types of organisms that lived in Precambrian times.

The natural production of DNA in each organism was studied by placing some of the mat into a plastic bag that was transparent to UV light. Some radioactive phosphate was added into the bag. (Phosphate is used by cells to produce DNA.) Every few hours, the amount of phosphate in the DNA of some of the cells was measured. The results for both bacteria and blue–green algae showed the same pattern of DNA production. At sunrise, the amount of phosphate in the DNA was high. DNA production then ceased at noon for three to six hours, resuming just before sunset. Photosynthesis occurred throughout the whole day.

Lynn Rothschild, head of the research team, concluded that the cells cease DNA production at noon because of the harmful UV light. The cells use this time to repair any DNA damage before they begin to divide again. This mechanism might give some unicellular organisms a natural advantage if the Earth's ozone layer continues to be destroyed.

a. What question were the researchers trying to answer?
b. Describe the experiment they set up.
c. Suggest improvements to their experiment design.
d. What were their results? What were their conclusions?
e. Often, the DNA damage caused by harmful UV light can lead to mutation. Are all mutations likely to affect the survival of an organism and its offspring? Explain your response.
f. What implications do these conclusions have for life on Earth if the ozone layer continues to break down?
g. Research and report on one of the following.
   - Australian research on the ozone layer
   - UV radiation and skin cancer
   - The ozone depletion and our health

Fully worked solutions and sample responses are available on your digital formats.

3.4 The evolution revolution

LEARNING INTENTION

At the end of this subtopic you will be able to describe the development of the Darwin and Wallace's theory of evolution and how it was refined over time.

3.4.1 The theory of evolution — bigger than one man

Do you and the apes that you see at the zoo share a common ancestor? This concept caused much controversy within both religious and scientific communities. The concept of organisms sharing common ancestors contributed to the development of the theory of evolution. Although this theory is usually credited to one man — Charles Darwin (1809–1882) — it is really a culmination of the ideas of many individuals both in Darwin's time and before it. With technological advances and new knowledge, refinements have been made to Darwin's theory and continue to be made. The theory of evolution itself is evolving.

3.4.2 Evolution ownership

Like many other scientific theories, although one person may be credited as its sole creator, it is really a story of awareness, relationships, passion and wonder. The development of a theory usually requires an appreciation of and connection to what has been before and the transfer of this knowledge to new discoveries. It often involves seeing links, patterns or connections that can tie all of the knowledge together into a new framework of understanding.

gradualism the theory that suggests the Earth's geological features were due to the cumulative product of slow but continuous processes

catastrophism the theory that the Earth was changed only by sudden catastrophes rather than evolutionary processes

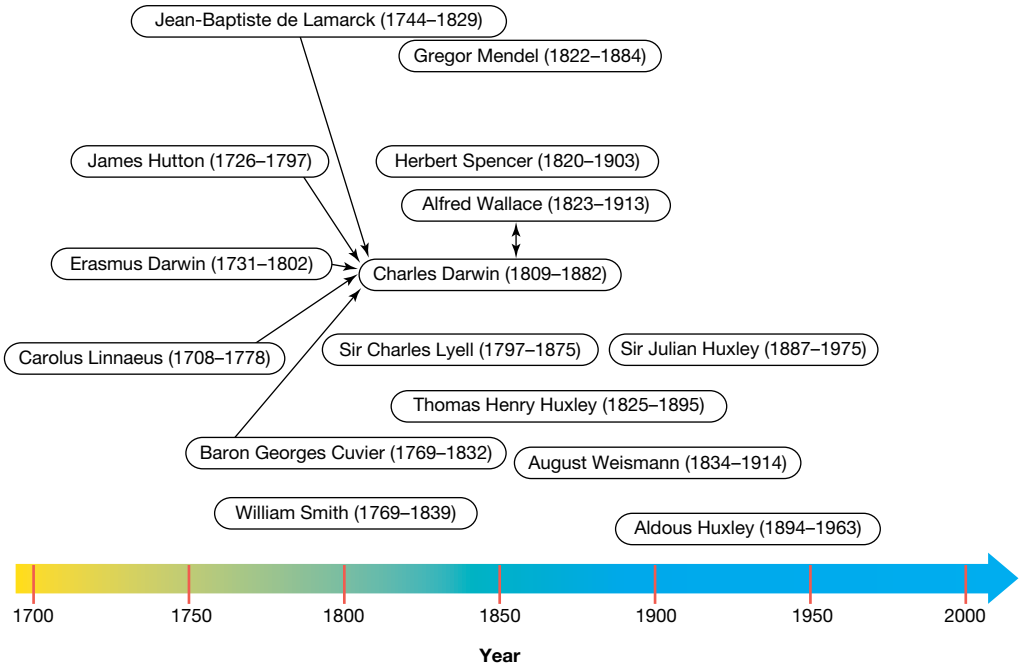

FIGURE 3.21 The theory of evolution is a culmination of ideas from many different individuals.

SCIENCE AS A HUMAN ENDEAVOUR: The history of evolution

Grandpa sows his own seeds: Erasmus Darwin

Erasmus Darwin (1731–1802) was not only a British physician and leading intellectual of his time, but also Charles Darwin's grandfather. He believed that all living organisms originated from a single common ancestor and in 1794 published *Zoonomia* — a book that sowed the seeds for later ideas regarding the theory of evolution.

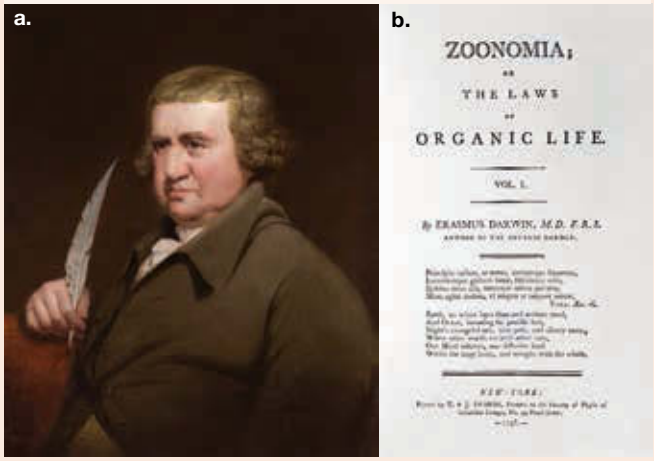

FIGURE 3.22 **a.** A portrait of Erasmus Darwin (1731–1802) **b.** *Zoonomia*, the work Darwin published

An underground time machine

James Hutton (1726–1797) proposed the theory of **gradualism**, which suggested that Earth's geological features were due to the cumulative product of slow but continuous processes (the earlier theory of **catastrophism** stated that changes were brought about by sudden, dramatic catastrophes). He used money from farming and his invention of a process for manufacturing the chemical sal ammoniac to devote his life to his scientific quests.

Not until almost ten years after he presented his theories to the Royal Society of Edinburgh in 1785 were they taken seriously enough to be vigorously attacked. Hutton's response was to publish *Theory of the Earth* in 1795. Hutton's geological theories were built upon by others who also observed evidence that contradicted the theological teachings of the time.

English surveyor William Smith (1769–1839) made great contributions to the development of geology and could be considered the 'father of English geology'. He is credited with creating the first nationwide geological map (more information can be found in his biography), *The Map That Changed the World* (2002) and was the first person to make a systematic study of **fossils**.

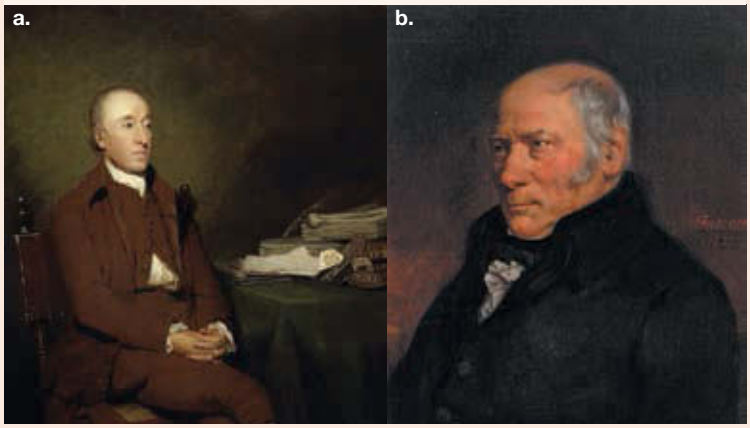

FIGURE 3.23 **a.** James Hutton (1726–1778) **b.** Geologist William Smith (1769–1839), credited with creating 'the map that changed the world'

Smith's work as a surveyor took him down into mines where he observed different layers of rocks (strata) and the fossils that they contained. Smith noticed a regular pattern to the distribution of types of fossils in the particular rock layers in the different locations where he worked. This pattern suggested that the Earth must be very old and that successive strata had been laid down one on top of the other. His observations also suggested that different types of organisms had appeared, lived for a while, and then been replaced by others.

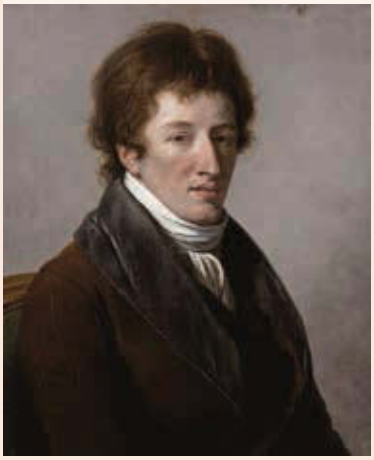

FIGURE 3.24 Baron Georges Cuvier (1797–1875)

Born in the same year as William Smith, Baron Georges Cuvier (1769–1832) played a key role in the development of **palaeontology** (the study of fossils). He is credited with recognising that fossils in deeper strata were older than those in strata closer to the surface. (This idea of strata is explored in section 3.9.4.)

Sir Charles Lyell (1797–1875) was born the year that James Hutton died. He incorporated Hutton's gradualism into **uniformitarianism theory** — the antithesis of catastrophism. Lyell also played a key role in Darwin's decision to finally publish, and formally presented Darwin's (and Wallace's) theory of evolution to the scientific community in 1858.

Use it or lose it!

Jean-Baptiste de Lamarck (1744–1829) was one of the first scientists to suggest that populations of organisms changed over time and that old species died out and new species arose. He believed that if a particular feature was not used, it would eventually be lost over succeeding generations. He also suggested that characteristics acquired within the lifetime of an individual could be passed on to its offspring. The example often given to describe this theory relates to the long necks of giraffes. Lamarck's explanation would be that the giraffes had to reach the leaves higher up in the trees, stretching their necks. He would then suggest that the lengthened necks that resulted from this stretching were passed on to their offspring.

fossils evidence of life in the past

palaeontology study of organisms of the geological past as represented by their fossil remains

uniformitarianism theory a theory based on the concept that the Earth is changed by natural forces that occur gradually over time

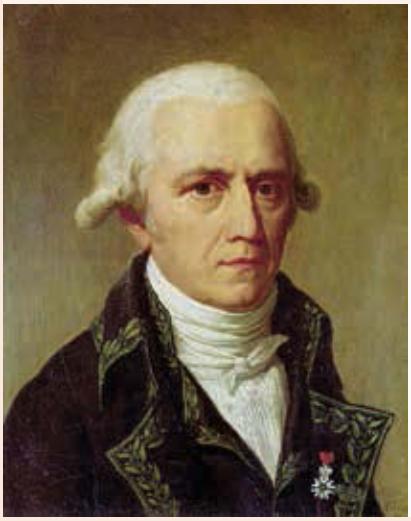

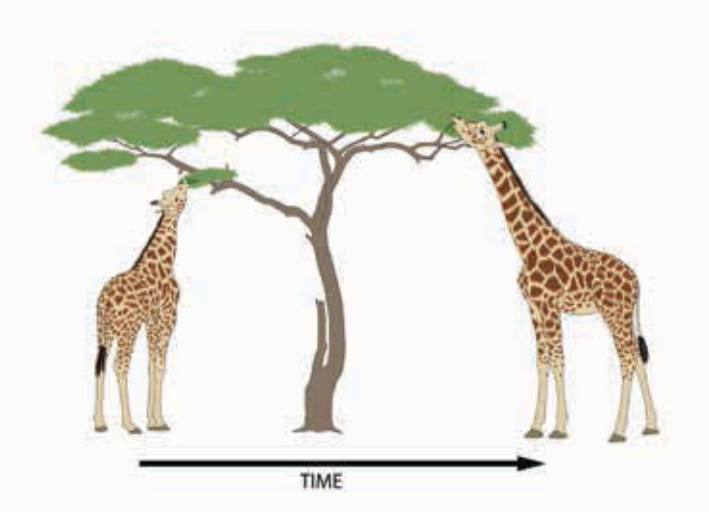

FIGURE 3.25 Jean-Baptiste de Lamarck (1744–1829) and his ideas behind the evolution of giraffes over time, in which they stretch their necks up to taller trees

Jean-Baptiste de Lamarck is often referred to in terms of the 'use and disuse' and acquired inheritance theories. Both Darwin and Wallace studied Lamarck's work before formulating their own theories. Although his theories have been discredited in favour of Darwin's, they are making a comeback in new findings in the science of epigenetics.

Seeds of inheritance

Gregor Mendel (1822–1884), an Austrian monk, used peas of different colours and shapes in his experiments and is responsible for the development of the fundamentals of the genetic basis of inheritance. Although most of his work was destroyed, his gene idea was recognised 34 years after his death and provided a mechanism for natural selection.

Living around the same time as Mendel, Herbert Spencer (1820–1903) suggested the concept of survival of the fittest. Born 12 years after Mendel, August Weismann (1834–1914) demolished Lamarck's theory of the inheritance of acquired traits, and is well known for his experiment where he cut the tails off mice to collect evidence that tail loss during the parent's lifetime was not inherited by their offspring. He later also suggested that chromosomes were the basis of heredity.

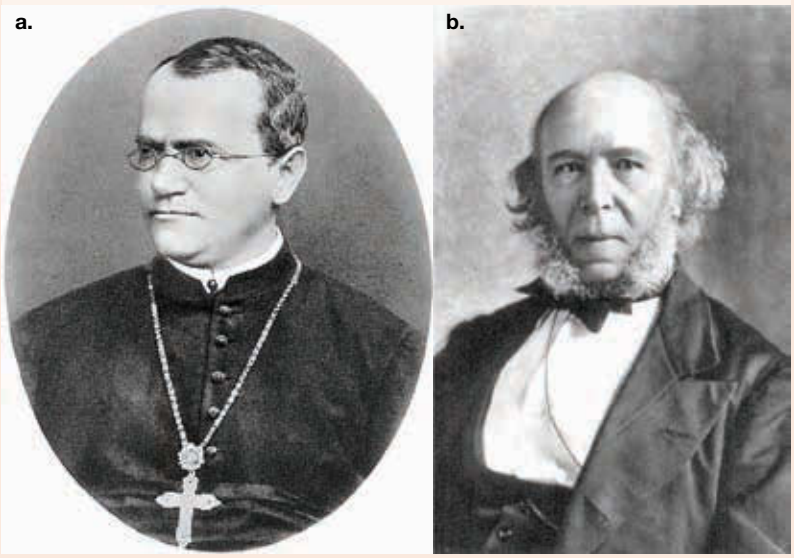

FIGURE 3.26 **a.** Gregor Mendel (1822–1884) used peas of different shapes and colours to collect data that provided him with patterns of inheritance. **b.** Herbert Spencer (1820–1903) suggested the concept of survival of the fittest.

Darwin's journey of selection

In 1831, a 22-year-old Charles Darwin set sail on a five-year voyage on the HMS *Beagle*. It was a journey that would greatly change his views on life. He noted the similarities and differences in the flora and fauna inhabiting the different regions that he visited. His observations made him question the belief at the time that the Earth was only a few thousand years old and that its organisms were the unchanging work of a creator.

Darwin was particularly puzzled by the features of animals on the Galápagos Islands near South America. On these islands, he noticed a number of different species of finches that were similar in size and colour, but that varied in the size and shapes of their beaks. He recorded that these variations made them more suited to particular types of foods.

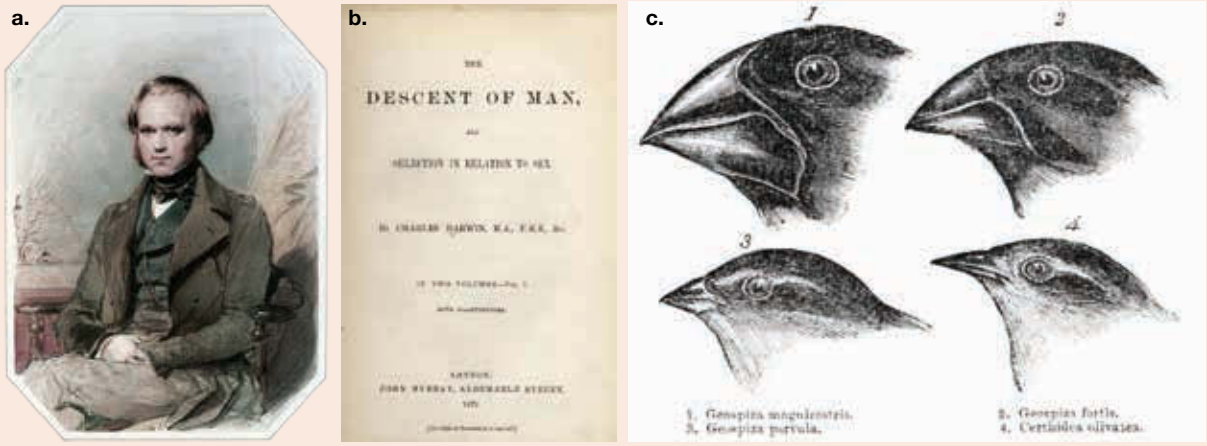

FIGURE 3.27 **a.** Charles Darwin (1809–1882) **b.** Darwin's findings were published in *The Origin of Species* **c.** Sketches of some of Darwin's finches

Darwin's doubts doubled

By the time Darwin had sailed from Galápagos, his observations and awareness of the ideas of the geologist Sir Charles Lyell (who had been influenced by James Hutton) led him to doubt the church's position that the Earth was static and only a few thousand years old. He was particularly influenced by Lyell and Hutton's views that geological change resulted from slow, continuous actions rather than sudden events.

After returning home in 1837, Darwin began his notebooks on the origin of different species and in 1844 (at 35 years of age), wrote his essay *On the Origin of Species*. Aware of the controversy that such ideas might fuel, he left this essay unpublished for over ten years.

Why do some die and some live?

While Darwin continued to develop his theory, an English naturalist reached the same conclusion. His name was Alfred Wallace (1823–1913). Wallace was a school teacher with a passion for botany and collecting plants and insects. Like Darwin, Wallace had travelled extensively and made many detailed observations of variations in the species that he came across. In 1848, he began a series of expeditions, first to the Amazon and later to the Malay Archipelago where he stayed for eight years.

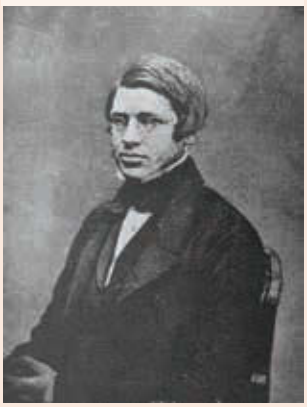

FIGURE 3.28 Alfred Wallace (1823–1913)

In February 1858, while he was recovering from a bout of malaria, Wallace remembered reading a book titled *An essay on the Principle of Population* (1798). This book was written by the mathematician, economist and founder of demography Thomas Malthus (1766–1834), and had also influenced Darwin's thinking. Wallace connected what he had remembered from this book to his observations. It is documented that the idea of survival of the fittest then came to him in a flash. In his autobiography, *My Life: A Record of Events and Opinions* (1905), Wallace wrote:

> *It occurred to me to ask the question, why do some die and some live? And the answer was clearly that, on the whole, the best fitted lived.*

Within two evenings, Wallace had written an essay on his theory of evolution and sent it to Darwin in the next mail.

Publication of Darwin's and Wallace's findings

Imagine the shock of seeing your life's work summarised in a letter, sent to you for comment on its possible publication. This is what must have happened when Darwin opened Wallace's letter describing his theory of evolution. This forced Darwin to reconsider publishing his previously unpublished work on his theory. Given his wife and family's religious connections, this must have been a difficult personal time for him and later for his family.

On the advice of Sir Charles Lyell and the eminent botanist Sir Joseph Hooker, Darwin decided to publish his work along with Wallace's essay in a joint paper. In July of 1858, Sir Charles Lyell presented Darwin's previously unpublished 1844 essay along with Wallace's work to the Linnean Society of London. Later, in 1859, Darwin finally published his book *On the Origin of Species by Means of Natural Selection*. Many people were outraged by the suggestion that humans could be related to apes. Many debates and arguments took place about the theory of evolution. A young anatomist, Thomas Henry Huxley (1825–1895), fought the case for evolution in many public debates. He did this so fiercely that he became known as 'Darwin's bulldog'. Eventually, the scientific community came to accept Darwin's theory, some even expressing embarrassment at not having thought of such a simple explanation before.

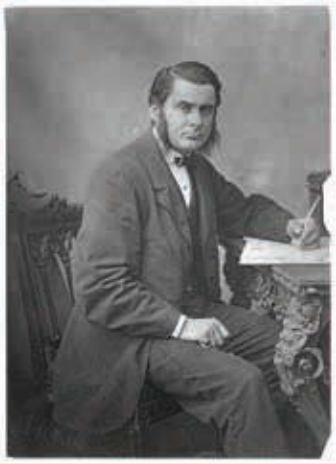

FIGURE 3.29 Thomas Henry Huxley (1825–1895) was often described as 'Darwin's bulldog'.

Developing the theory of natural selection

Darwin's theory was different from others in that it included a process by which evolution could occur. Although this process is often referred to as 'survival of the fittest', he called it natural selection. He believed that by this process a single species could have given rise to many new species, and that these new species were much better suited to the environment in which they lived. This theory is further examined in subtopic 3.5.

Some view this as the time when science broke away from religion. Would it still have occurred if Wallace had not sent his theory to Darwin? Would the theory of the less well-known Wallace have been taken seriously? Given the changing ideas and new knowledge being discovered at that time, would someone else have come up with the same idea?

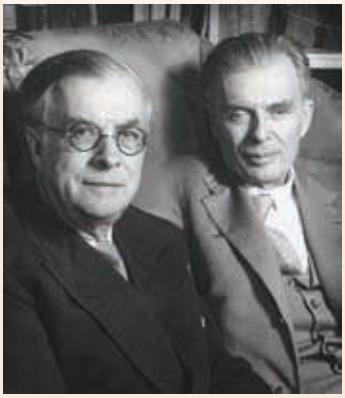

FIGURE 3.30 Julian Huxley 1887–1975 with his brother Aldous (1894–1963)

Brave new world

Two other Huxleys have had an impact on how we see the world. Both of these are the grandsons of Thomas Henry Huxley. Sir Julian Huxley (1887–1975) was involved in the formulation of Darwinian evolution that incorporated developments in genetics and palaeontology. Aldous Huxley (1894–1963) was the author of novels that both inspired and caused fear, as well as increasing public awareness of the possible implications of science for our future humanity. The novels *Brave New World* (1932) and *Island* (1962) (and their subsequent movies) have caused many to pause, reflect and consider the potential ethical issues that new scientific discoveries and their applications may hold for our species.

on Resources

Interactivity The voyage of the *Beagle* (int-5877)

assess on Additional automatically marked question sets

3.4 Exercise

learnON

To answer questions online and to receive **immediate feedback** and **sample responses** for every question, go to your learnON title at www.jacplus.com.au.

Select your pathway

LEVEL 1	LEVEL 2	LEVEL 3
Questions 1, 3	Questions 2, 5	Questions 4, 6

Remember and understand

1. State whether the following statements are true or false. Rewrite any false statements to make them true.
   a. The development of a scientific theory usually requires an appreciation of — and connection to — what has been before, and the transfer of this knowledge to new discoveries.
   b. The development of a scientific theory can involve seeing links, patterns or connections that can tie all of the knowledge together into a new framework of understanding.
   c. When Charles Darwin published his theory of natural selection, it was immediately accepted and supported by the scientists and community of his time.
   d. Charles Darwin proposed that new species that resulted as a result of natural selection were less suited to the environment in which they lived.
   e. Within the theory of natural selection there is no variation in inherited characteristics in a species.
   f. The science fiction author of *Brave New World* was the grandson of Thomas Henry Huxley (also known as 'Darwin's bulldog' due to his passion in defending the theory of evolution).
2. Match the contributor to their contribution(s) in the following table.

Contributor	Contribution
a. Alfred Wallace	A. Believed that if a particular feature was not used, it would eventually be lost over succeeding generations and that characteristics acquired within the lifetime of an individual could be passed on to its offspring
b. Baron Georges Cuvier	B. Considered the 'father of English geology' and credited with creating the first nationwide geological map
c. Charles Darwin	C. Credited (along with Charles Darwin) with the theory of evolution through natural selection
d. Charles Lyell	D. Incorporated James Hutton's gradualism into the uniformitariaism theory and played a key role in Darwin's decision to finally publish
e. Erasmus Darwin	E. Lived between 1820 and 1903 and suggested the concept of survival of the fittest
f. Hubert Spencer	F. Often described as 'Darwin's bulldog', and had his own adventures in his early twenties aboard the HMS *Rattlesnake*
g. James Hutton	G. Played a key role in the development of palaeontology and is credited with recognising that fossils in deeper strata were older than those closer to the surface
h. Jean-Baptiste de Lamarck	H. Argued that all organisms orginated from a single common ancestor and in 1794 published *Zoonomia* — a book that sowed the seeds for later ideas regarding the theory of evolution
i. Thomas Henry Huxley	I. Developed the theory of gradualism, which suggested that Earth's geological features were the cumulative product of slow but continuous change
j. William Smith	J. Wrote *On the Origin of Species* and is credited (along with Alfred Wallace) for the theory of evolution through natural selection

3. a. Who are the two people most commonly credited with developing the theory of evolution?
   b. What did Darwin conclude from the observations he made during his voyage on the HMS *Beagle*?

Apply and analyse

4. a. Outline two differences between Lamarck's 'use it or lose it' theory and the theory of natural selection.
   b. How did Lamarck's theory provide a basis for the theory of natural selection?

Evaluate and create

5. Outline the contributions of the following to the theory of evolution: Julian Huxley, August Weismann, Charles Lyell and Thomas Henry Huxley. Evaluate the importance of each of these contributions.
6. SIS Use the timeline in figure 3.21 and information in this subtopic to answer the following questions.
   a. Research the time period in which these scientists grew up.
   b. Find out what life was like and the sorts of beliefs that were held by the majority in the society in which they lived. Collect resources and record notes to summarise your findings.
   c. Find out more about the people and books mentioned (for example, *Zoonomia* (1794), *Theory of the Earth* (1795), *An Essay on the Principle of Population* (1798), *Principles of Geology* (1830–33), *On the Origin of Species* (1859) and *The Map That Changed the World* (2002)) and their contributions to our scientific understanding of the world in which we live.
   d. Add other social, cultural, religious, political or historical events to the timeline. Select one of the scientists and incorporate this information into what life must have been like for them. Comment on the influence that their contributions to the theory of evolution may have had on their personal lives. Do you think that some of today's scientists also face social pressures in regard to their work?
   e. Suggest where the discovery of DNA would fit into the timeline. Discuss the effect that this has had on the evolution theory.

Fully worked solutions and sample responses are available in your digital formats.

3.5 Natural selection

LEARNING INTENTION

At the end of this subtopic you will be able to outline the processes involved in natural selection and provide examples of changes caused by natural selection in particular populations.

3.5.1 Best suited

Survival of the fittest is more than having muscles, being tough or working out at the gym. It's about being better suited to a particular environment and having an increased chance of surviving long enough to be able to have offspring that will take your genes into the next generation.

Consider the moth in figure 3.31. Because it is able to camouflage, it is less visible to predators. Therefore, it is more likely to survive and pass on its genes to its offspring. This enables it to be fitter in its environment.

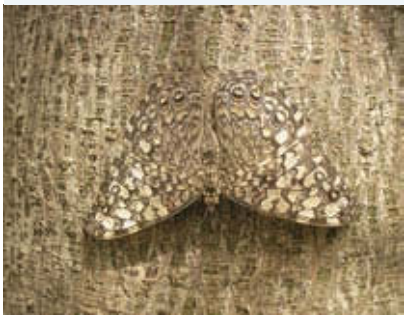

FIGURE 3.31 Can you see the moth in this image?

3.5.2 The mechanism for evolution

Vive la différence!

We are all different! Our differences increase the chance of survival of our species. If our environmental conditions were to change, some of us might have an increased chance of surviving over others. Those who survive might then pass on any genetically inherited advantage to their children, who would also have an

increased chance of survival — at least unless the environment changed to their disadvantage. If this happened, other variations may have increased chances of survival. This is what the theory of evolution and natural selection is all about.

The process of natural selection

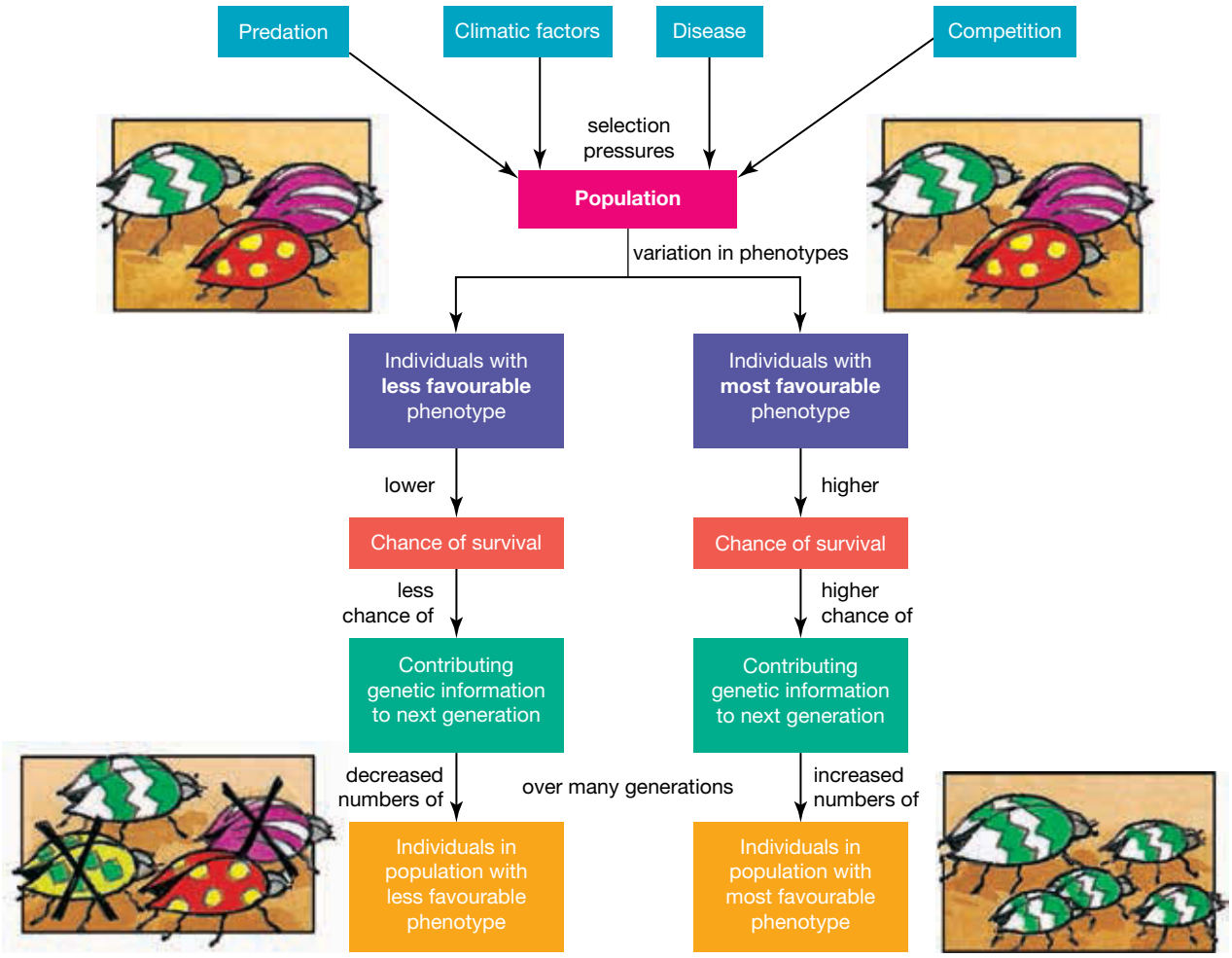

FIGURE 3.32 How selection and variation influence natural selection and evolution

Darwin and Wallace's theory of evolution included the suggestion that the mechanism for evolution was natural selection. Natural selection relies on two main factors: *variation and selection* (refer to figure 3.32 and sections 3.5.3 and 3.5.4).

The steps of natural selection

1. *Variation* of inherited characteristics occurs in a species and some of these variations will increase the chances of surviving in a particular environment.
2. Under certain selective pressures, members with favourable traits will have an increased chance of survival over others. This is known as *selection*.
3. Surviving members have an increased chance of reproducing and passing on their inherited traits to their offspring.
4. Over time and many generations, organisms will possess traits that are better suited to their environment and so increase their chances of survival.

ewbk-6616

int-8162

3.5.3 Variation

The theory of natural selection starts with the observations that

- more individuals are produced than their environment can support
- individuals within populations are usually different from each other in some way — they show variations.

According to this theory, some of these variations will provide an increased chance of survival over other variations within a particular environment. In other words, some variations will provide individuals with a competitive advantage.

Favourable variations

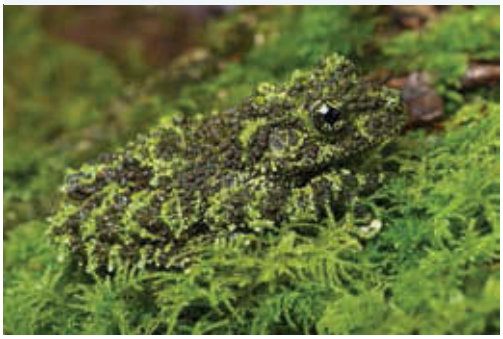

FIGURE 3.33 This frog is able to camouflage and hide from predators.

Individuals that possess a favourable variation (or phenotype) will have an increased chance of reproducing and passing on this variation (through their genes) to their offspring, such as the frog in figure 3.33. If a predator comes into this environment, it would have difficulty finding and eating the frog. Inheritance of this variation (or phenotype) will also increase the chances of survival of the offspring and, hence, the possibility that they will contribute their genes into the next generation. Over time and many generations, if this variation continues to provide a selective advantage, the number of individuals within a population that show the favourable variation will increase.

Less favourable variations

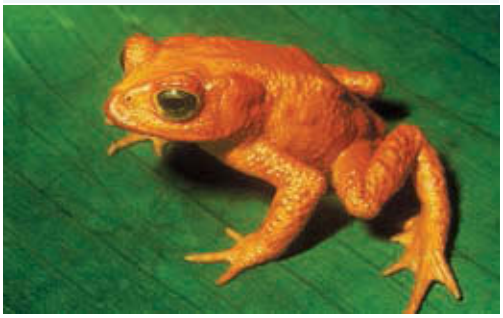

Individuals that have less favourable variations or are not as well suited to their environment (such as the frog in figure 3.34) will not be able to compete as effectively. For example, if a predator that eats frogs comes into the environment, this frog will be easily spotted. They may die young or produce few or no offspring. Therefore, they will have a limited contribution to the gene pool of the next generation. This will lead to a decrease in the number of individuals with that particular variation within the population.

FIGURE 3.34 The extinct golden toad (*Incilius periglenes*) could not survive in changing conditions, which included changing climates and possible infections.

on Resources

Video eLessons Camouflage (eles-2702)
Natural selection in peppered moths (eles-4233)

3.5.4 Selection

Organisms live within ecosystems, which are made up of various living (biotic) and non-living (abiotic) factors. These factors contribute to selecting which variations provide the individual with an increased chance of surviving. It is for this reason that these factors may be referred to as **selective pressures** or **selective agents**.

Selective pressures determine which variations provide a selective advantage and which have a disadvantage. They are a driving force for natural selection. These pressures may be biotic or abiotic.

selective pressures factors that contribute to selecting which variations will provide the individual with an increased chance of surviving over others

selective agents the different living (biotic) and non-living (abiotic) agents that influence the survival of organisms

Biotic factors that may act as selective agents include:

- predators
- disease
- competitors
- prey
- mating partners.

Abiotic factors that may act as selective agents include:

- temperature
- shelter
- sunlight
- water
- nutrients.

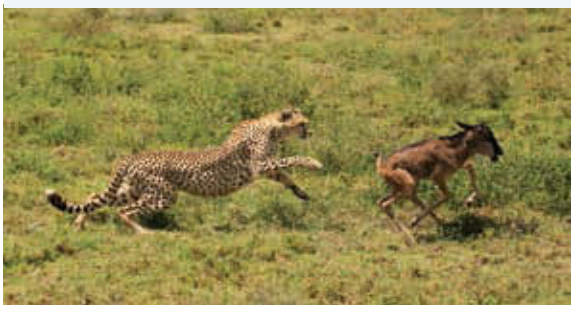

FIGURE 3.35 Predators are a selective agent for their prey: prey that are faster or better at hiding have an advantage.

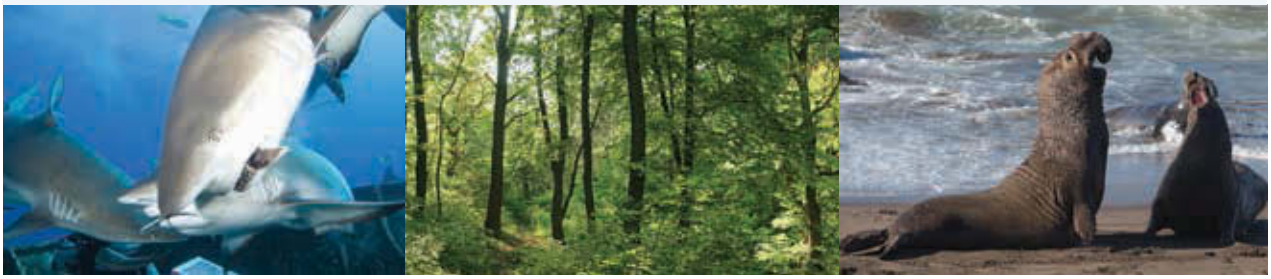

FIGURE 3.36 Can you suggest different selective pressures that may affect these organisms? What features might give them an increased chance of survival?

Competition

Individuals within a population compete with each other for resources such as food, shelter or mates. Those with a selective advantage over other individuals are better able to compete for the resource.

There may be situations in which competing is not about resources, but about competing to not be eaten by a predator or killed by a particular disease. In this case, individuals with a particular variation that reduces their chance of being eaten or killed will have a higher chance of survival. For example, organisms that can better camouflage in their environments have a higher chance of survival than those with variations that stand out to predators. In other cases, some organisms may have genes that provide resistance to a certain disease, whereas others variants are killed.

3.5.5 Tales of resistance

Many mutations are harmful to the organism and decrease its chances of survival. Some, however, may actually increase chances of survival.

If a mutation results in a characteristic that gives the organism an increased chance of survival, it is more likely that the organism will survive long enough to reproduce and pass this trait on to the next generation.

If the organism's offspring inherit the genetic information for this new 'increased survival' trait, over time an increased proportion of the population may possess this trait.

This is the way in which populations of organisms can become resistant to methods that humans have used to kill them or control their population sizes. Those individuals within the population with the mutation that confers resistance to the control method live long enough to produce offspring who also possess the resistant characteristic. Over time, future generations are likely to contain increased numbers of individuals with resistance against the control method, making it no longer effective.

Resistant bacteria

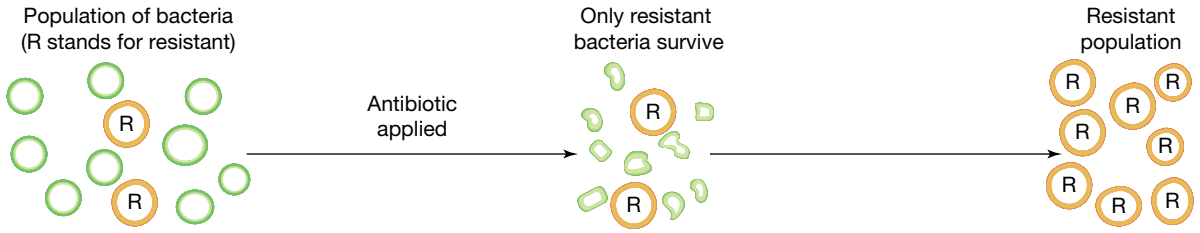

Mutation is the key source of genetic variation in asexually reproducing organisms. Unless a mutation occurs, organisms that reproduce asexually produce clones of each other and are genetically identical. Errors or changed sequences in their DNA during cell division can be the source of new alleles.

Prior to the discovery and use of penicillin, many people died from a variety of infections that can currently be treated with antibiotics. Penicillin and other antibiotics are drugs that can kill or slow the growth of bacteria. Referred to as 'magic bullets', these drugs revolutionised medicine. Although still widely used today, they are not as effective as they once were. Many bacteria have evolved to be resistant to them.

FIGURE 3.37 Mutations in bacteria can result in some individuals having resistance against antibiotics. When these bacteria reproduce, their offspring also show antibiotic resistance.

CASE STUDY: Multidrug-resistant tuberculosis

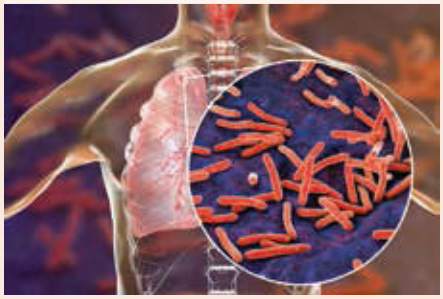

FIGURE 3.38 *Mycobacterius tuberculosis* is a rod-shaped bacterium that causes tuberculosis.

Multidrug-resistant tuberculosis (MDR TB) is a type of tuberculosis (TB). TB is a severe disease that is one of the world's greatest killers. Caused by the bacterium *Mycobacterium tuberculosis*, TB is transmitted through the air and usually targets the lungs of its hosts. MDR TB is of even more concern because it can result from being infected with bacteria that are resistant to two of the most effective drugs (isoniazid and rifampicin) used to treat TB. As well as working on the development of new TB treatments, scientists are focusing on improving communicable disease control programs.

Resistant bugs and bunnies

Variations due to mutation can also be advantageous in sexually reproducing organisms. The mutation may lead to a resistance to a particular pesticide, such as:

- insects developing resistance to the pesticide DDT (see figure 3.39)
- resistances to a particular viral disease, as in the case of some rabbits being resistant to the myxomatosis virus that was used to try to control their populations.

If some individuals within the population have a mutation that enables them to survive and reproduce, they may pass this trait on to their offspring, which will also be resistant. An increase in the number of organisms within the population resistant to the pesticide or virus reduces the effectiveness of the control method.

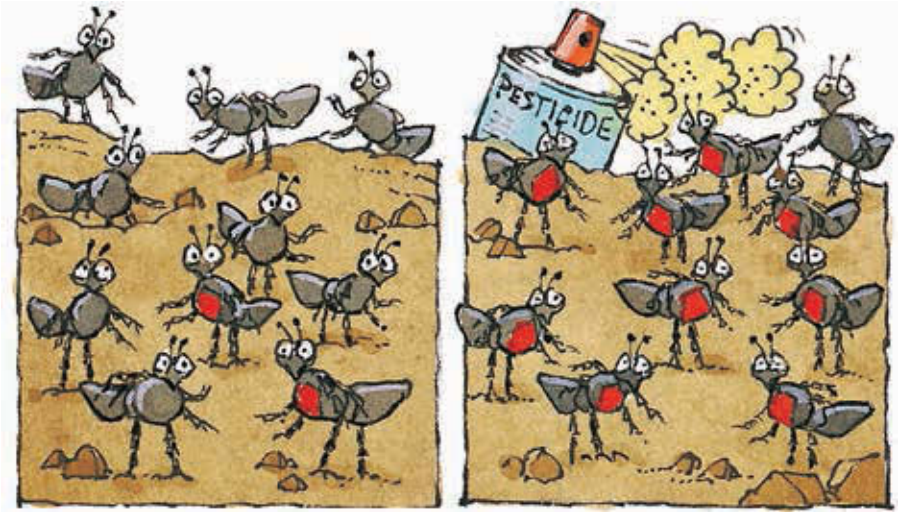

FIGURE 3.39 Mutations in flies can result in some individuals having resistance against a particular pesticide. When these flies reproduce, their offspring also show pesticide resistance.

on Resources

Weblinks Multidrug-resistant tuberculosis
Multidrug resistant tuberculosis in Australia and our region
Resistance in mosquitoes

elog-0749

INVESTIGATION 3.2

Modelling natural selection

Aim

To use a model to simulate natural selection

Materials

- 100 green toothpicks (or rubber bands)
- 100 red toothpicks (or rubber bands)

Method

1. Write a clear hypothesis for your investigation.
2. Scatter 50 green toothpicks and 50 red toothpicks over an area of grass measuring at last 10 m × 10 m. The toothpicks represent caterpillars.
3. Allow your team mate 15 seconds to 'eat' (pick up) as many of the caterpillars as she or he can.
4. Count how many caterpillars of each colour were eaten. That will tell you how many caterpillars of each colour are left in the grass. Record these figures in your results table.
5. Allow the caterpillars to 'breed'. For every pair of caterpillars of a particular colour, add a third caterpillar of the same colour. (For example, if you have 15 green toothpicks (7 pairs) and 10 red toothpicks (5 pairs) left in the grass, you should scatter an additional 7 green and 5 red toothpicks.) Record the number of each type of caterpillar after breeding in your result table.
6. Your team mate can now have two further 15-second feeding frenzies. After each feeding frenzy, record the number of each type of caterpillar left in the grass, and allow the caterpillars to 'breed'.

Results

Copy and complete the following table.

TABLE The number of toothpicks ('caterpillars') remaining after each cycle

Time	Number of caterpillars	
	Green	Red
Start	50	50
After first feeding frenzy		
After first mating		
After second feeding frenzy		
After second mating		
After third feeding frenzy		
After third mating		

Discussion

1. By the end of the experiment, were there more green or red caterpillars? Explain why.
2. Explain why one colour of caterpillar may eventually disappear or become less abundant in the population.
3. Explain how this experiment models natural selection.

Conclusion

Sum up your findings from this investigation, relating these findings to variation, selection and natural selection, and linking back to your aim and hypothesis.

ACTIVITY: Creating a natural selection cartoon

Search the internet for cartoons and simulations on natural selection. Then use the best ideas to create your own cartoon, comic strip, picture story book or animation.

a. Design and construct your own organism.
b. Give this organism a name and describe the environment in which it lives.
c. Use this organism as the common ancestor for four other variations of the organism.
d. Construct each variation, giving each a name and describing how the variation increases its chances of survival in its environment.

on Resources

eWorkbook Natural selection (ewbk-6618)

assesson Additional automatically marked question sets

3.5 Exercise

learnON

To answer questions online and to receive **immediate feedback** and **sample responses** for every question, go to your learnON title at www.jacplus.com.au.

Select your pathway

LEVEL 1	LEVEL 2	LEVEL 3
Questions	Questions	Questions
1, 4, 6, 11	2, 3, 7, 9, 13	5, 8, 10, 12, 14

Remember and understand

1. State whether the following statements are true or false. Rewrite any false statements to make them true.
   a. Natural selection is about being better suited to a particular environment and having an increased chance of surviving long enough to be able to have offspring that will take your genes into the next generation.
   b. The mechanism for evolution is natural selection.
   c. Individuals within a population that have less favourable variations or that are not as well suited to their environment will not be able to compete as effectively as those with more favourable variations.
   d. Biotic and abiotic factors within ecosystems may contribute to selecting which variations provide the individual with an increased chance of surviving, and may be referred to as selective pressures or selective agents.
   e. Mutation is the key source of genetic variation in asexually reproducing organisms.
   f. Mutations in bacteria can result is some individuals having resistance against antibiotics, but when these bacteria reproduce, their offspring will not show antibiotic resistance.
2. a. Identify three resources for which individuals within a population may compete.
   b. Identify three examples of (i) biotic and (ii) abiotic selective pressures or selective agents.
3. Explain how variation within populations increases the chances of survival of the species.
4. Describe what is meant by the term *natural selection*.
5. Outline the link between natural selection and evolution.
6. Describe a link between mutation, variation and resistance to a pesticide or antibiotic.
7. Using diagrams, explain how bacterial resistance may rapidly increase in a population of bacteria.

Apply and analyse

8. A population of bears have natural variation in the thickness of their fur.
   The average temperature in the area in which the bears live dropped by 12 °C due to changed environmental conditions. Over time, the number of bears with thicker fur increased in the population.
   a. What was the selective pressure in this scenario?
   b. Explain the process that allows the bears with thicker fur to increase in number.
9. SIS Myxomatosis (caused by *Myxoma virus*) was used as a method to control rabbit populations in Australia. However, it is no longer effective. Suggest reasons for the ineffectiveness of a previously effective method of control.
10. In several infectious diseases (for example, MDR-TB and Golden Staph), the treatments are no longer effective because the pathogens (for example, bacteria) that cause them are resistant to it. Find out more and report on an example of this.

Evaluate and create

11. Construct a flowchart to describe natural selection using the following terms.
    - Predation
    - Competition
    - Variation in phenotypes
    - Climatic factors
    - Less favourable
    - Disease
    - Over many generations
    - Genetic contribution to next generation
    - Decreased numbers
    - Increased numbers
    - Selection pressures
    - Population
    - Lower chance
    - Survival
    - Phenotype
    - Individuals
    - Higher chance
    - Most favourable

12. DDT was a pesticide used to kill mosquitoes. It is no longer effective and has caused some unexpected environmental and ecological issues.
    a. Research the pesticide DDT and its history and use, and outline your findings.
    b. Identify ecological and environmental concerns about the use of DDT.
    c. Suggest (and, if possible, discuss) reasons for the gradual decrease in DDT's effectiveness as a pesticide.
13. Penicillin was a very effective antibiotic against a number of different types of bacteria
    a. Research penicillin and describe its history and its use.
    b. Outline reasons some bacteria are now resistant to penicillin.
    c. Explain how this resistance may affect humans.
    d. Should we still use penicillin to treat bacterial infections? Justify your response.
14.

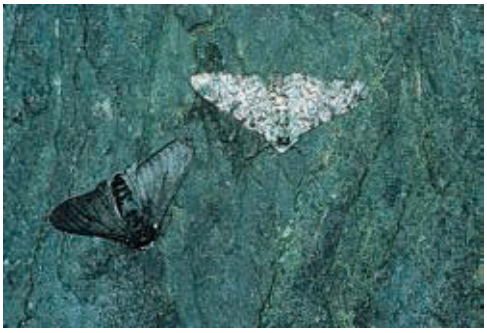

SIS The English peppered moth, *Biston betularia*, rests on tree trunks during the day. Prior to 1850, this species had a speckled pale grey colour that effectively camouflaged it from predators as it rested on the pale lichen-covered trunks. In about 1850, a black version of this moth appeared. By 1895, these black moths made up about 98 per cent of the population.
    a. Research this species of moth. Outline your findings.
    b. Identify the source of the new variation.
    c. Investigate and describe what was happening in England between 1850 and 1895 that may have had an impact on the survival of these moths.
    d. Suggest why and how the number of black moths in the population increased so dramatically.

Fully worked solutions and sample responses are available in your digital formats.

3.6 Evolution and speciation

LEARNING INTENTION

At the end of this subtopic you will be able to describe and provide examples of speciation, divergent evolution, convergent evolution and coevolution.

3.6.1 The formation of new species

Variation, struggle for survival, selective advantage and inheritance of advantageous variations form the basis for the theory of evolution by natural selection. They also provide an explanation for how new species arise.

New species are continually arising. In 2018 alone, over 200 new species were discovered.

The formation of new species is called **speciation**. Organisms are classified as different species when they are unable to produce fertile and viable offspring through reproduction.

speciation formation of new species

The process of speciation

1. Variation exists in the initial population.
2. A barrier separates an initial population into two or more smaller populations that cannot interbreed (reproductive isolation).
3. Each population is exposed to different selection pressures, resulting in the selection of different variations or phenotypes (through natural selection).
4. Over time, the populations may become so different that even if they were brought back together, they could be unable to produce fertile offspring.

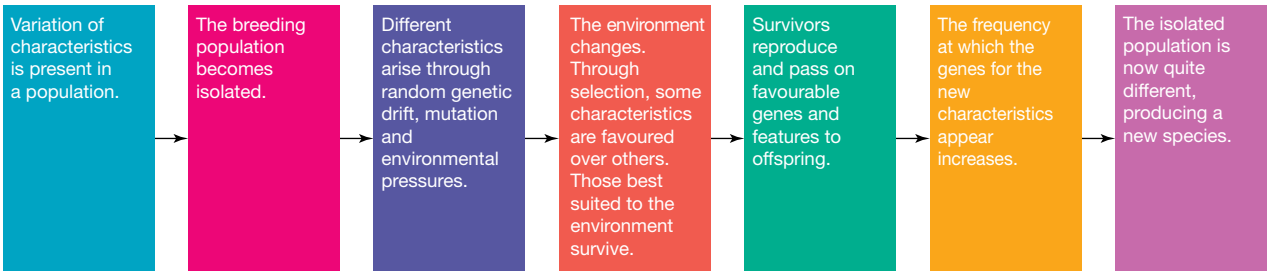

FIGURE 3.40 Speciation is a process by which a new species develops from another.

Examples of barriers

Barriers dividing species come in many different forms. The easiest way to visualise this is often through geographical barriers, such as being separated by a mountain or a stream (as shown in figure 3.41).

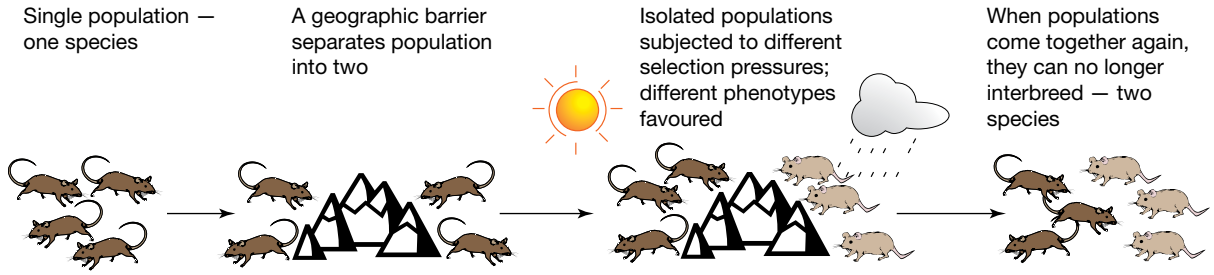

FIGURE 3.41 During speciation, populations are exposed to different selective pressures.

Types of speciation

Speciation can be divided into two main types depending on the type of barrier. Speciation with a geographical barrier is referred to as **allopatric**. Speciation with non-geographical barriers is known as **sympatric**.

Examples of barriers that can cause sympatric speciation include:

- *Temporal:* differences in timing of reproduction, such as different times of mating or different times to reach sexual maturity.
- *Behavioural:* differences in behaviours, such as mating rituals.
- *Mechanical:* differences in structures.

3.6.2 Patterns of evolution

Phyletic evolution occurs when a population of a species progressively changes over time to become a new species (this is much less common).

Branching evolution or **divergent evolution** is more common; in this case, a population is divided into two or more new populations that are prevented from interbreeding. When different selection pressures act on each population, different characteristics are selected for. Over generations, these new populations may become so different from each other that they can no longer interbreed and produce fertile offspring. At this point, they have become two different species.

DISCUSSION

Why do you think phyletic evolution is much less common than divergent evolution?

allopatric a type of speciation where populations are separated by a geographical barrier

sympatric a type of speciation where populations are separated by a barrier that is not geographical

phyletic evolution when a population of a species progressively changes over time to become a new species

divergent evolution when a population is divided into two or more new populations that are prevented from interbreeding

Other patterns of evolution can also be observed. These are not mechanisms of speciation, but rather ways in which species evolve similar traits due to similarities in selective pressures.

Examples of these include:

- **Convergent evolution** occurs when organisms develop traits with similar functions due to being in similar selective pressures. These traits evolve independently and are not seen in a common ancestor.
- **Coevolution** occurs when the evolution of one organism occurs in response to changes in another organism.

Divergent evolution

Divergent evolution is a type of evolution in which new species evolve from a shared ancestral species.

At some point in history a barrier has divided the population into two or more populations. This barrier has interfered with interbreeding between the populations, causing them to become reproductively isolated. This process is shown in figure 3.42, and is a mechanism of speciation.

Adaptive radiation

Adaptive radiation is said to have occurred when divergent evolution of one species results in the formation of many species that are adapted to a variety of environments. Darwin's finches (figure 3.43) and Australian marsupials (figure 3.44) are two examples. Australian marsupials are thought to have evolved from a common possum-like ancestor.

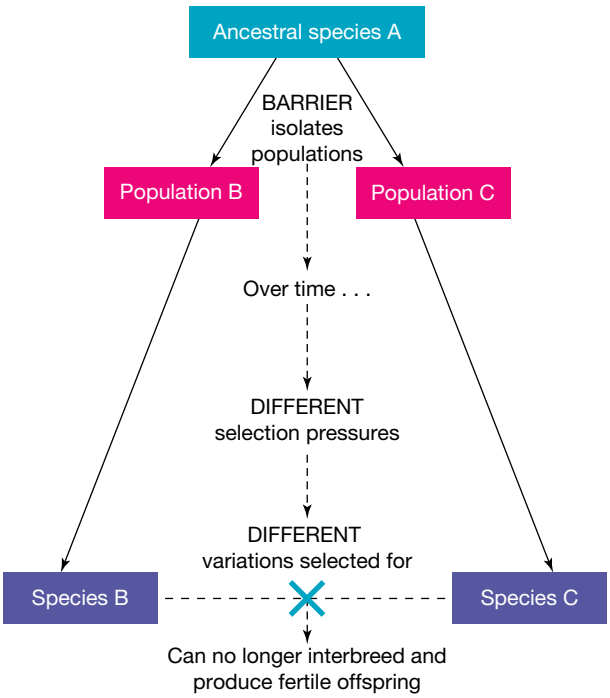

FIGURE 3.42 Divergent evolution

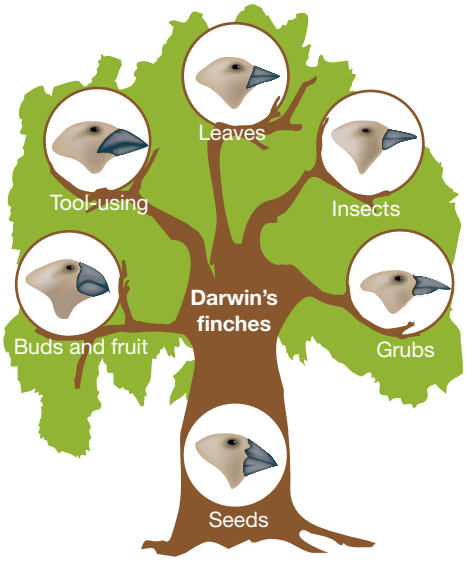

FIGURE 3.43 Darwin's finches are examples of adaptive radiation. They share a common ancestor but over time have developed into various species that suit a particular environment.

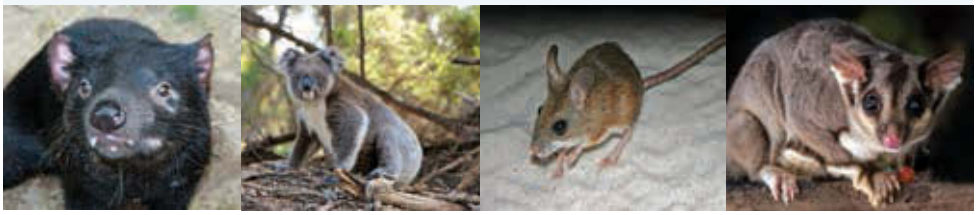

FIGURE 3.44 Marsupials show adaptive radiation because they have evolved from a common ancestor but, due to different selection pressures, different characteristics have been selected.

convergent evolution tendency of unrelated organisms to acquire similar structures due to similar environmental pressures

coevolution the process in which two species evolve in partnership so that they depend on each other

adaptive radiation when divergent evolution of one species results in the formation of many species that are adapted to a variety of environments

Homologous structures

Species that share a common ancestor often have characteristics that result from this. These structures are known as homologous structures. **Homologous structures** provide important evidence for evolution, and will be further explored in section 3.10.2.

It is important to note that homologous structures are as a result of divergent evolution. These structures (for example, the forelimb in various organisms) have similar structures. However, they have evolved from a common ancestor to have different functions, as a result of species adapting to different niches within ecosytstems.

on Resources

Video eLesson These finches are very different but have a common ancestor (eles-2919)

homologous structures body structures that can perform a different function but have a similar structure due to their evolutionary origin

Convergent evolution

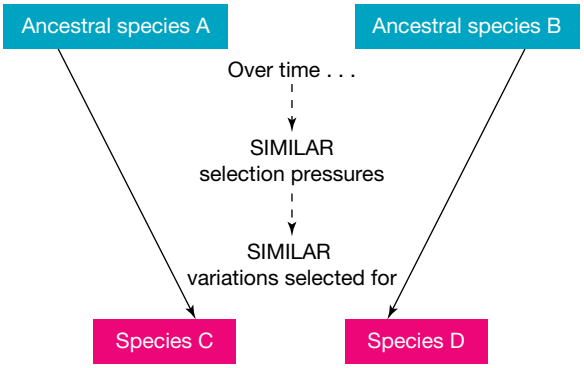

FIGURE 3.45 Convergent evolution

In divergent evolution, different selection pressures lead to the selection of different variations in evolution from a common ancestor, leading to the formation of new species.

Convergent evolution is the opposite. While it is also an evolutionary process, it does *not* result in the formation of new species and is therefore is not a mechanism of speciation.

Convergent evolution is the result of similar selection pressures in the environment selecting for similar features or adaptations. These adaptations have not been inherited from a common ancestor, but rather have evolved independently.

Figure 3.46, for example, shows four species. All have snouts suited to eating similar food, but none of them is related.

FIGURE 3.46 **a.** The Australian echidna, **b.** African aardvark, **c.** South-East Asian pangolin and **d.** South American anteater share similar features. These features were selected for because they gave a selective advantage in obtaining food supply in their environment, rather than because of a recent common ancestry.

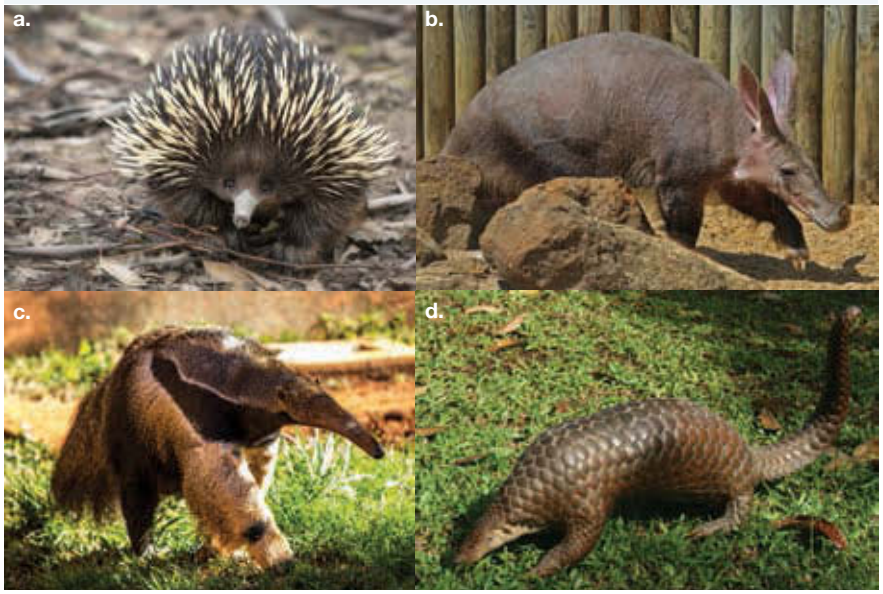

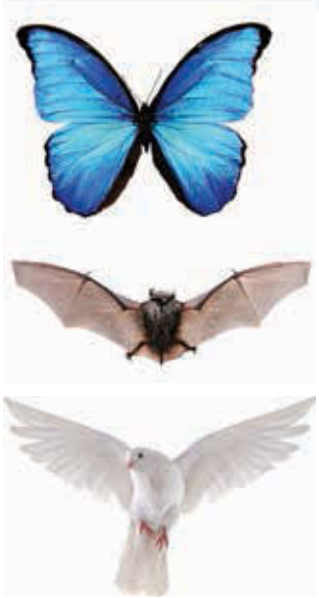

FIGURE 3.47 Convergent evolution can be seen in the wings of butterflies, bats and birds.

Analogous structures

Unrelated species living in very similar environments (with similar selection pressures) in different parts of the world have evolved similar structures. For example, the fins of a dolphin and a shark (seen in figure 3.48), or the wings of a bat and a butterfly (seen in figure 3.47), are the result of convergent evolution. Structures that perform the same role but have different evolutionary origins are called **analogous structures**.

analogous structures body structures that perform a similar function but may not have a similar basic structure

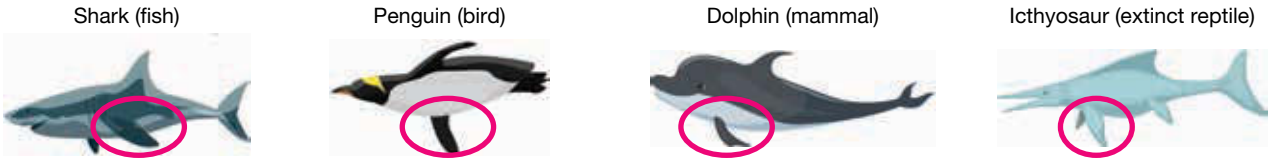

FIGURE 3.48 Convergent evolution can be seen in the fins of sharks, wings of penguins and flippers of dolphins.

Coevolution

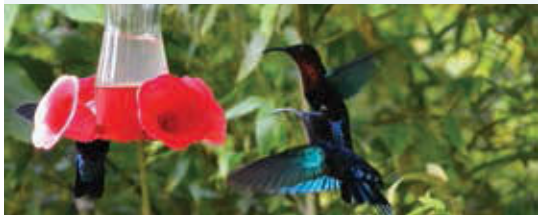

FIGURE 3.49 As a result of evolution, the shape of the hummingbird's beak allows it to obtain nectar that is deep within flowers.

The evolution of one organism can sometimes be in response to another organism. Examples of this coevolution include parasites and their hosts, or birds and plants. If you look at the features of birds and the flowers they pollinate, you may notice some birds have evolved specialised features, such as beaks that are well suited for obtaining nectar from a flower with a particular shape. The plants have evolved flowers of a particular colour that may be attractive to its pollinator, and nectar that not only attracts but also rewards the bird for its task of being involved in pollination.

on Resources

eWorkbooks	Isolation and new species (ewbk-6620) Patterns of evolution (ewbk-6622)
Video eLesson	How a new species evolves (eles-0162)
Weblink	Reproductive barriers
assesson	Additional automatically marked question sets

3.6 Exercise

learnon

To answer questions online and to receive **immediate feedback** and **sample responses** for every question, go to your learnON title at www.jacplus.com.au.

Select your pathway

LEVEL 1	LEVEL 2	LEVEL 3
Questions 1, 3, 4, 7, 9	Questions 2, 5, 8, 12	Questions 6, 10, 11

Remember and understand

1. State whether the following statements are true or false. Rewrite any false responses to make them true.
   a. Australian marsupials show adaptive radiation because they have evolved from a common ancestor but, due to different selection pressures, different characteristics have been selected.
   b. Kangaroos and koalas belong to the same species.

c. Convergent evolution can result from different selection pressures in the environment selecting for different variations in evolution from a common ancestor.
d. Divergent evolution can result from similar selection pressures in the environment selecting for similar features or adaptations that have not been inherited from a common ancestor.

2. State four key ideas that formed the basis of the theory of evolution by natural selection.
3. Match the term to its most appropriate description in the following table.

Term	Description
a. Adaptive radiation	A. The evolution of organisms in response to each other, such as plants and their pollinators
b. Coevolution	B. The result of different selection pressures in the environment selecting for different variations in evolution from a common ancestor
c. Divergent evolution	C. When a population of a species progressively changes over time to become a new species
d. Phyletic evolution	D. When divergent evolution of one species results in the formation of many species that are adapted to a variety of environments

4. a. Distinguish between the terms *speciation* and *evolution.*
   b. Describe how a new species can be formed.
5. a. Compare and contrast *divergent evolution* and *convergent evolution.*
   b. Describe an example of divergent evolution.
   c. Describe an example of convergent evolution.
6. a. Outline the relationship between *adaptive radiation* and *divergent evolution.*
   b. Describe an example of adaptive radiation.
7. Use flowcharts to describe the following.
   a. Divergent evolution
   b. Convergent evolution

Apply and analyse

8.

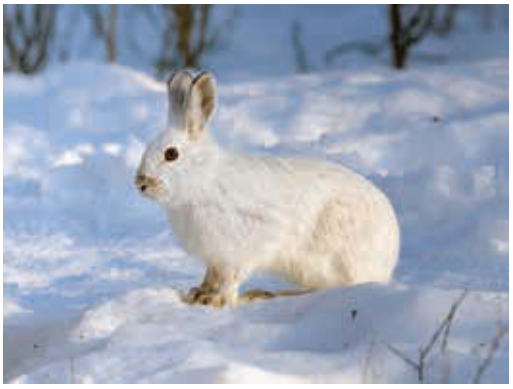

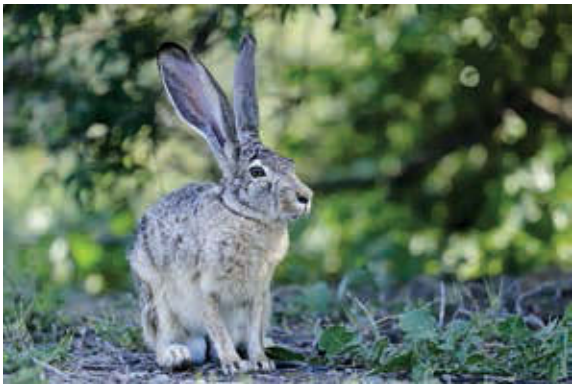

SIS The following figures show two species of North American hares that are closely related and share a common ancestor. The snowshoe hare, *Lepus americanus* (left), lives in northern parts of North America where it snows in winter. The black-tailed jack rabbit, *Lepus californicus* (right), lives in desert areas.

   a. Identify differences between these animals.
   b. Outline reasons for these differences.
   c. Describe how these differences came about.
   d. Is this an example of convergent evolution or divergent evolution? Justify your response.

9. Identify where each of the following figures belong in the convergent evolution table provided.

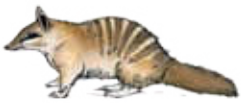

Numbat

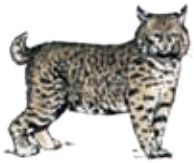

Bobcat

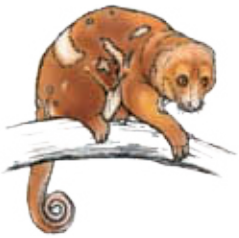

Spotted cuscus

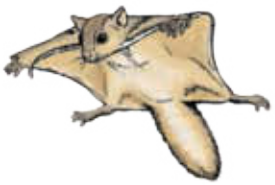

Flying squirrel

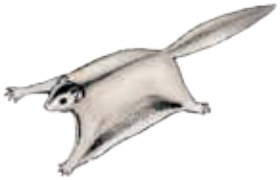

Sugar glider

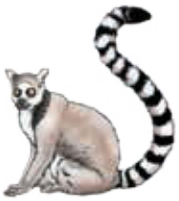

Lemur

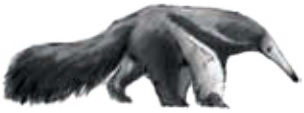

Anteater

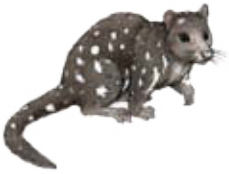

Spotted-tailed quoll

TABLE Examples of different placental mammals and Australian marsupials

Niche	Placental mammal	Australian marsupial
Anteater		
Cat		
Climber		
Glider		

10. a. Carefully examine each of the pairs of organisms i. to iv. as shown. Identify whether the following features of each pair is an example of convergent evolution or divergent evolution.
   i. Fins of the dolphin and shark
   ii. Nose of the numbat and anteater
   iii. Shape of the sea dragon and seahorse
   iv. Wing structure in European goldfinch and pine siskin (finch)

   b. Justify your responses.

   i.

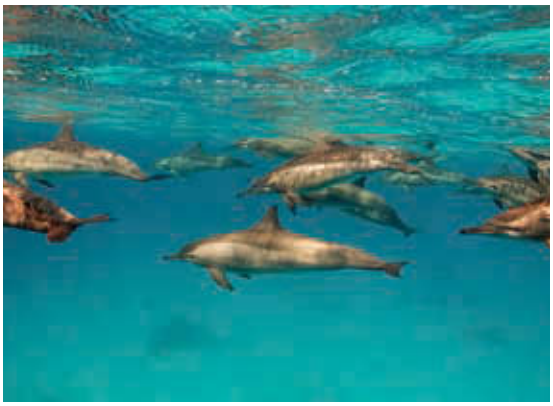

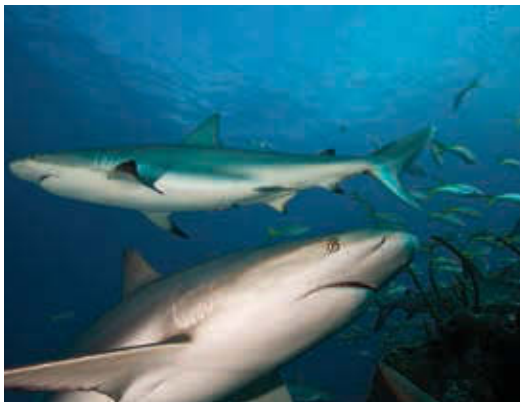

ii.

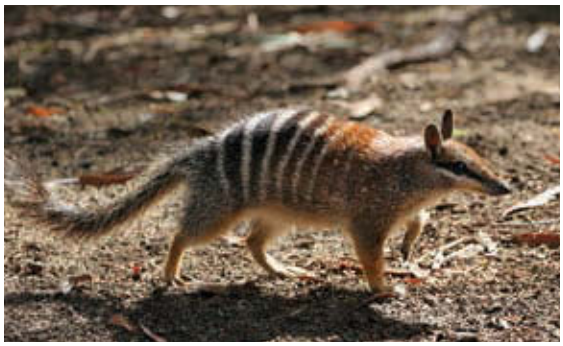

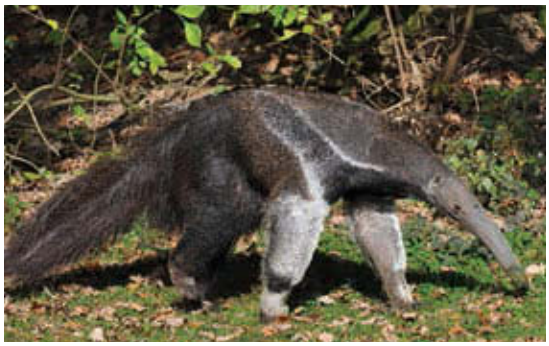

iii.

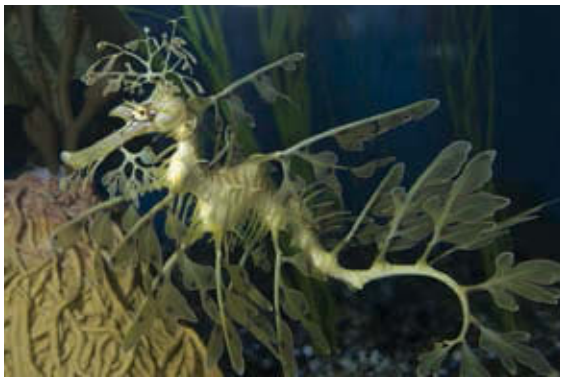

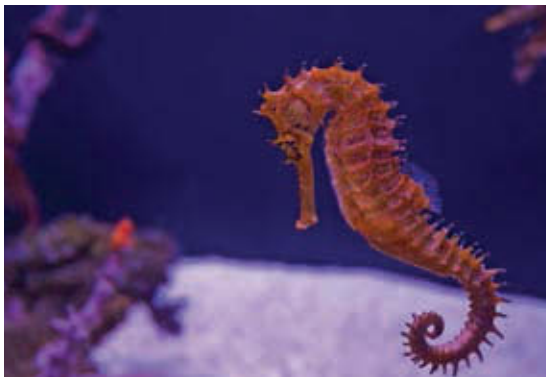

iv.

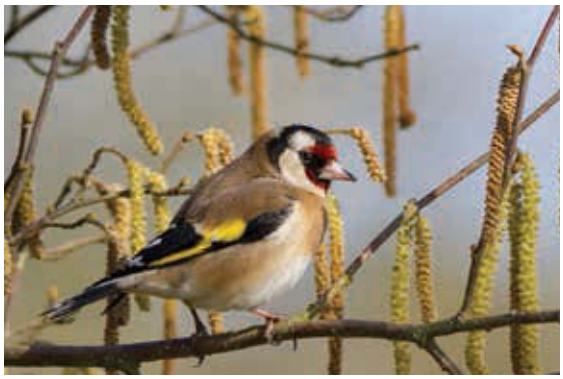

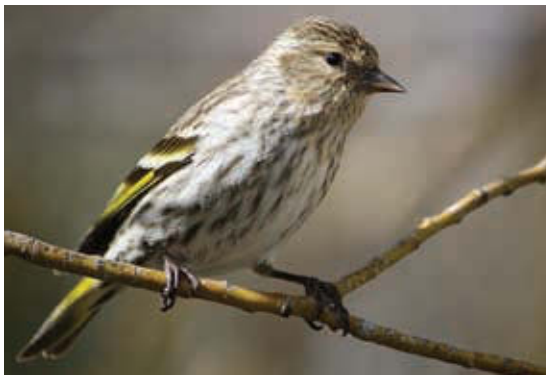

Evaluate and create

11.

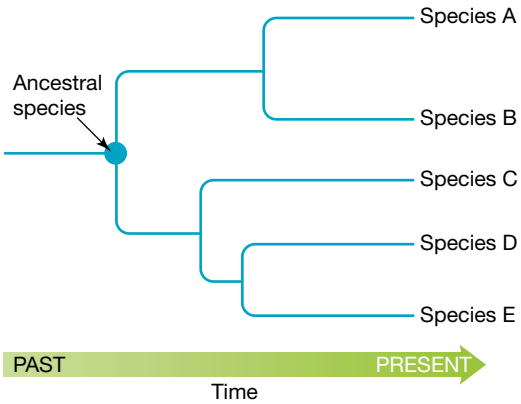

SIS The following figure shows how one ancestral species can undergo evolution and give rise to a number of new species.

a. Select a species that is currently alive on Earth.
b. Use the internet and other resources to find information about other species this organism is related to.
c. How long ago was your selected species thought to have diverged from each species you listed?

12.

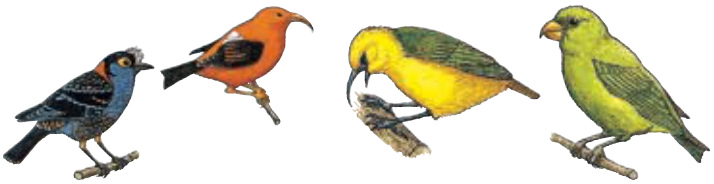

Honeycreepers are found only in the Hawaiian Islands and share a common ancestry. Examples of four species of honeycreepers are shown in the following figures
   a. Suggest reasons for their different appearance.
   b. Create a flowchart outlining the events that may have occurred to make honeycreepers look so different.

Fully worked solutions and sample responses are available on your digital formats.

3.7 Geological time and biogeography

LEARNING INTENTION

At the end of this subtopic you will be able to describe the theory of plate tectonics, and how the fossil record and biogeography provide evidence to support the theory of evolution.

3.7.1 Geological time

A long time ago, long before humans inhabited the Earth, the continents were joined together. If you could travel back in time 10 million years, not only would the continents look different, but life on Earth would also be very different from what it is today.

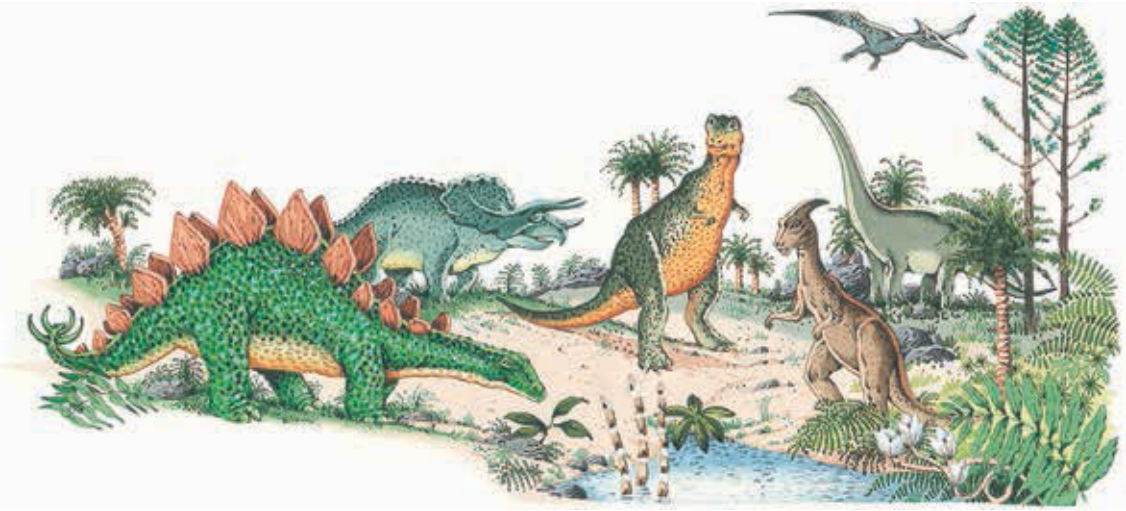

FIGURE 3.50 Dinosaurs roamed the Earth millions of years ago.

The Earth's current age is estimated to be around 4.6 billion years. Geologists have constructed a geological timeline that divides this time into five **eras**, some of which are further divided into **periods**. This timeline, with its divisions and information from fossil records, is shown in figure 3.51.

eras divisions of geological time defined by specific events in the Earth's history, divided into periods

periods subdivisions of geological time, divided into epochs

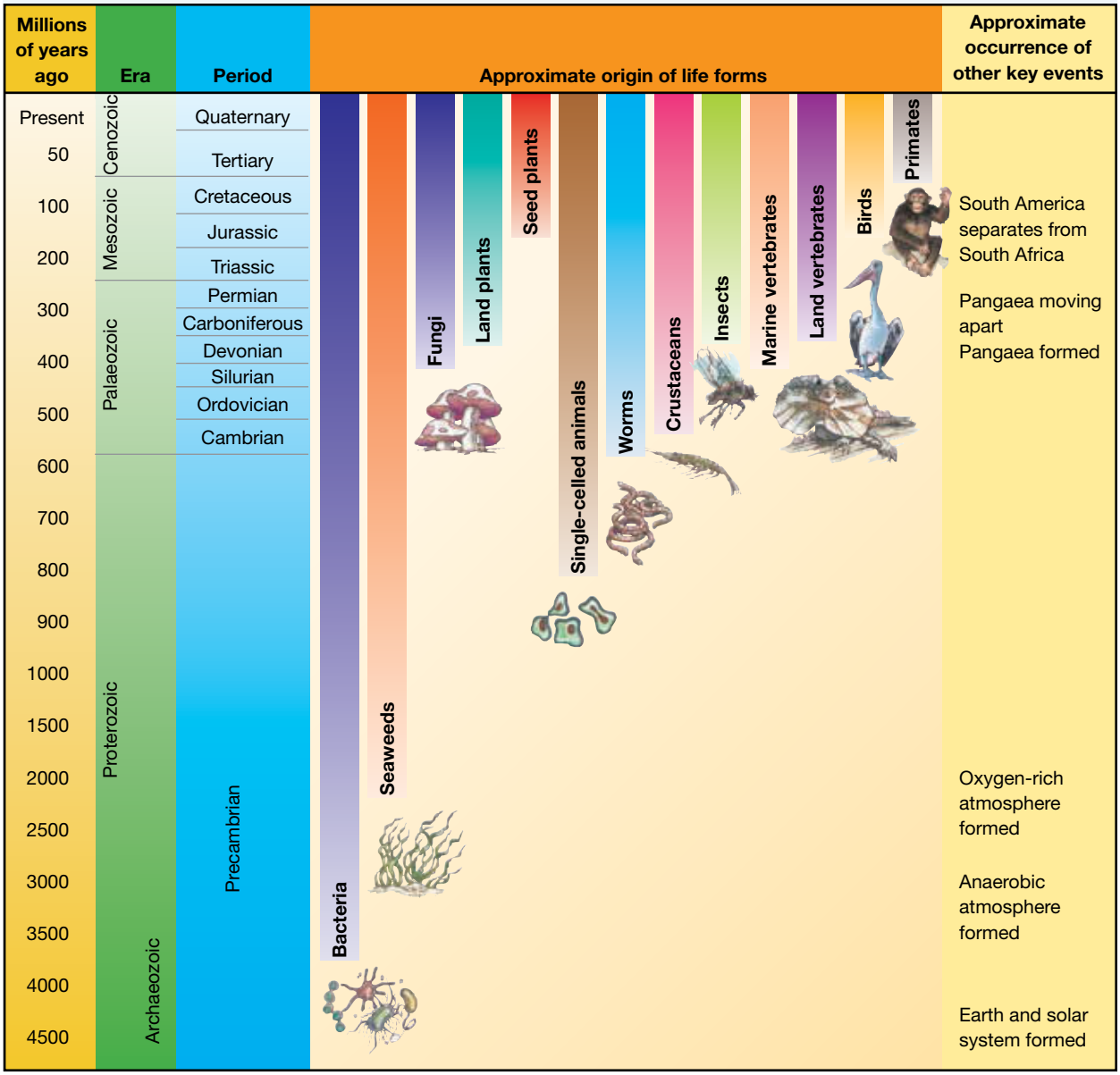

FIGURE 3.51 The fossil record provides an incomplete picture of life as it has existed on Earth.

EXTENSION: Microfossil evidence of life on Mars

Evidence that life may once have existed on Mars has been found inside a meteorite that landed in Antarctica. The meteorite has been dated at about 13 000 years old. Examination of thin slices of the meteorite under an electron microscope has suggested the presence of microfossils of single cells. This is significant because it is thought that life on Earth also started out as single cells.

elog-0751

INVESTIGATION 3.3

4.6 billion years of history

Aim

To construct a timeline of the history of the Earth

Materials

- roll of toilet paper, cash register tape or similar
- pens or markers

Method

1. Use the roll of paper to create a timeline of the history of the Earth. Begin by choosing an appropriate scale to represent the 4.6 billion years of history.
2. Indicate the events shown in figure 3.51 on your timeline.

Results

Create a copy of your timeline, outlining the events that you showed and the scale you used.

Discussion

1. A student was describing the evolution of life on Earth and wrote, 'For much of Earth's history, not much happened'. Is this statement justified?
2. Explain why a long roll of paper is necessary to construct this timeline.

Conclusion

Summarise the history of the Earth and link your findings back to your aim.

on Resources

eWorkbook Geological time (ewbk-6626)

Weblink Geological time

plate tectonics theory describing the movement of parts of the Earth's crust, called plates, and explaining the events at the boundaries between the plates

3.7.2 Moving plates

The theory of **plate tectonics** suggests that the Earth's crust is divided into about 30 plates, each about 120 kilometres thick. These plates move several centimetres each year, sliding past, pushing against or moving away from each other.

The movement of the Earth's crust due to plate tectonics can be seen in many everyday locations, such as in Thingvellir Park (shown in figure 3.52), which lies on the boundary between the North American and Eurasian tectonic plates. Evidence of plate movement can be seen in the formations of the land and rocks, which match in such a way that it can be assumed they were once joined together.

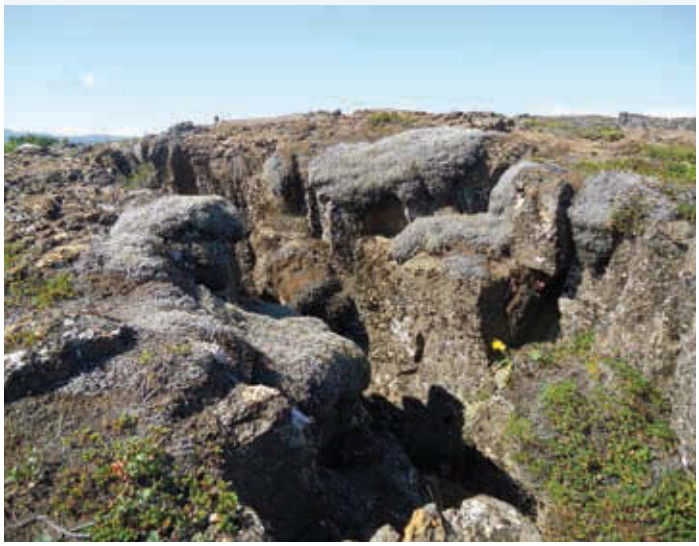

FIGURE 3.52 Thingvellir Park, Iceland, showing matching shapes of land and rocks

From Pangaea to Gondwana

Over millions of years, some of these plates have moved further and further apart, separating what was once a single landmass into the continents that we know today. Scientists believe that Australia was once part of **Pangaea**, a giant landmass that comprised all the land on Earth. About 200 million years ago, Pangaea moved apart to form two supercontinents — **Laurasia** and **Gondwana**, as shown in figure 3.53.

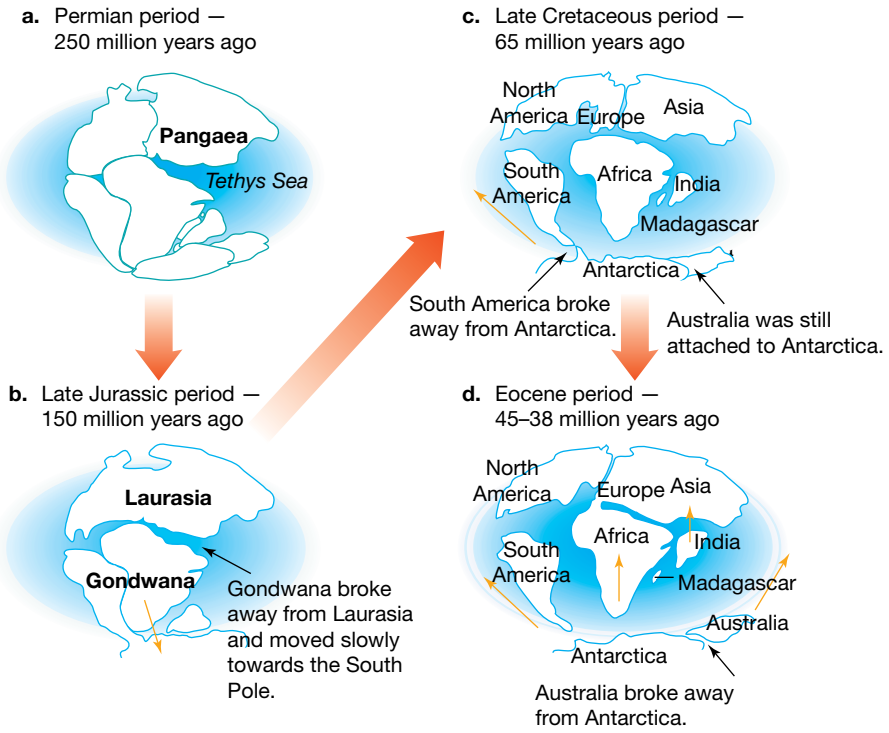

FIGURE 3.53 Laurasia in the Northern Hemisphere consisted of the plates that would eventually become North America, Greenland, Europe and Asia. In the Southern Hemisphere, Gondwana consisted of the plates that would become South America, Africa, India, Antarctica and Australia.

on Resources

Video eLessons How did we get here? (eles-1776)
Supercontinent Pangaea and sea Tetis (eles-2705)

Weblinks Where you walk between two continents at Thingvellir National Park
The Pangaea pop-up TED Talk
Plate tectonics and Alfred Wegener

3.7.3 Plate tectonics — the evidence

Although the theory of plate tectonics is now widely accepted among scientists, this was not always the case. A theory proposed by Alfred Wegener (1880–1930), a German meteorologist, geophysicist and polar researcher, laid some of the groundwork for this theory.

In 1915 Wegener published his theory of **continental drift** — which introduced the idea of crustal movement. Wegener's ideas were controversial because while he had observational evidence, he did not have an explanation for why the continents moved. Some of Wegener's lines of evidence focused on observations of a jigsaw-type pattern — that is, geological and tectonic fit — and fossil evidence.

Pangaea a giant continent that existed 200 million years ago and broke into two parts called Laurasia and Gondwana

Laurasia one of the continents formed when Pangaea broke up

Gondwana one of the continents formed when Pangaea broke up, part of which became Australia

continental drift the theory that the continents of Earth have moved to different locations over time

Decades of further international investigations by numerous scientists has improved our understanding of the mechanism behind movement of continents. This new understanding has resulted in the replacement of the theory of continental drift with that of the theory of plate tectonics.

The evidence that supports the theory of plate tectonics includes:

- the physical fit between continents (for example, similarities in the outline of coastlines such as eastern South America and West Africa)
- remarkable similarities between rock and crystal structures at the edges of continents
- data showing that continents are still moving apart (for example, Australia is moving northwards at the rate of about seven centimetres every year)
- jigsaw pattern, and geological and tectonic fit.

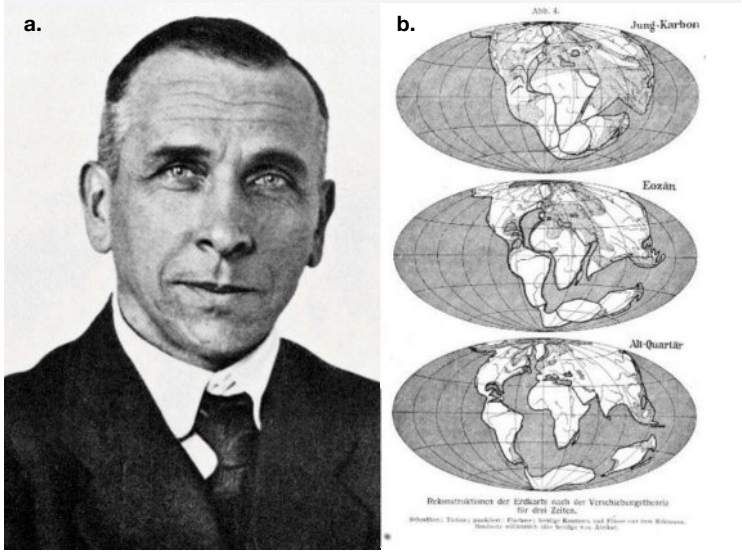

FIGURE 3.54 **a.** Alfred Wegener (1880–1930) **b.** Wegener's earliest maps showing continental drift

3.7.4 Biogeography

Biogeography refers to the geographical distribution of species and provides evidence for the theory of evolution. Observations by Charles Darwin and Alfred Russel Wallace of this distribution contributed to their development of the theory of evolution. For example, Darwin observed that islands with similar environments in different parts of the world were not populated by closely related species but with species related to those of the nearest mainland. He concluded that the species originated in one area and then dispersed outwards.

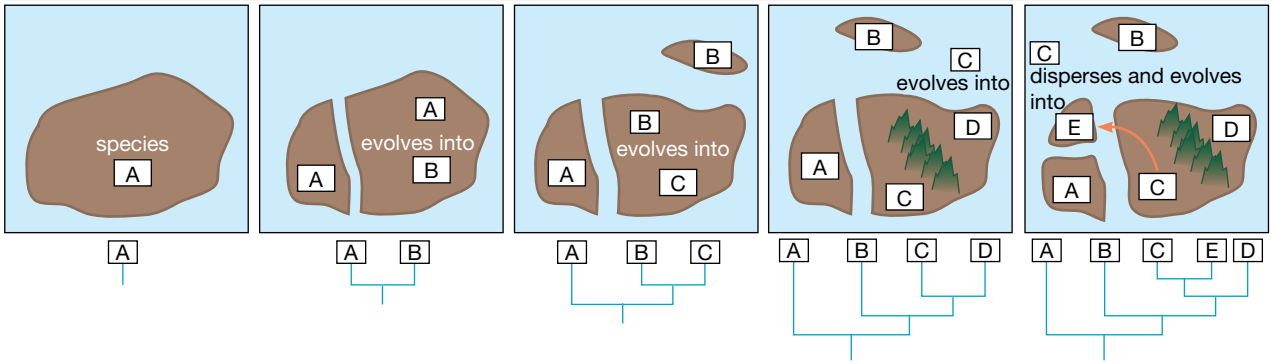

FIGURE 3.55 Biogeography and the location of species can be used to understand divergent evolution and speciation.

In exploring biogeography, understanding both continental drift and the positioning of tectonic plates is vital in order to understand when species may have diverged.

biogeography geographical distribution of species

Fossil evidence

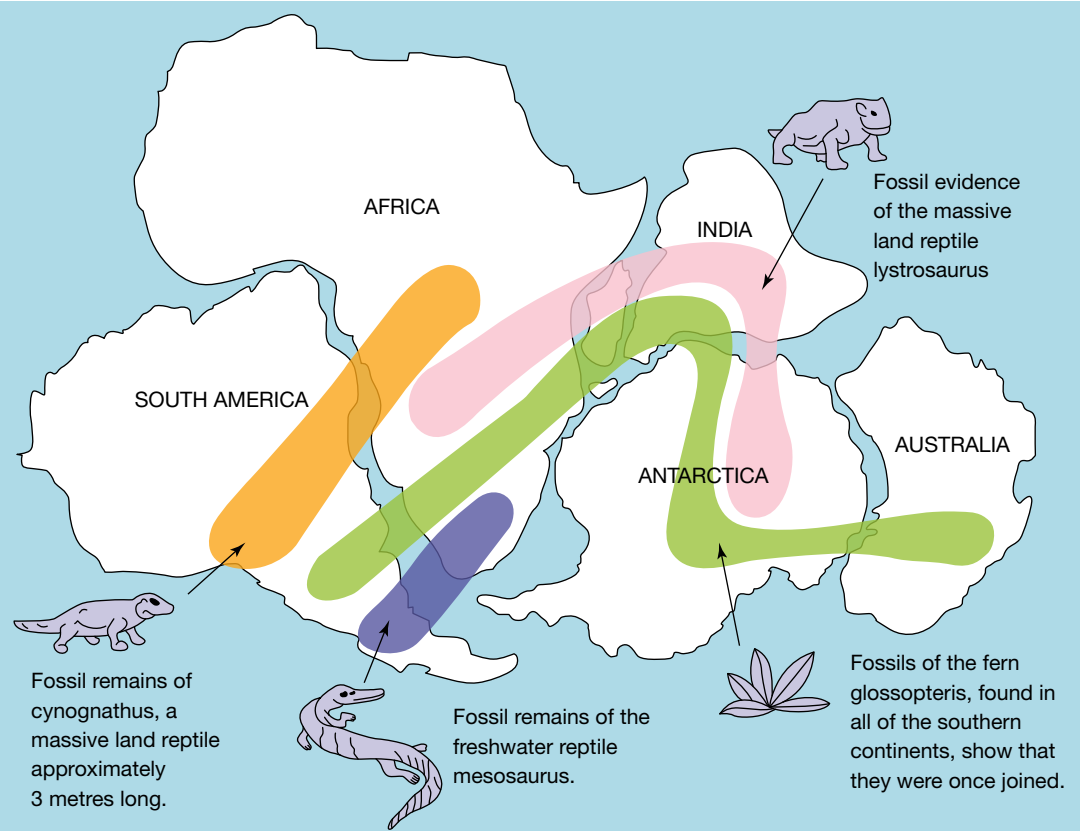

FIGURE 3.56 Fossil patterns across continents

Fossil evidence suggests that the continents were once joined. Figure 3.56 shows some examples of how fossils provide this evidence.

Fossils of the land-dwelling dinosaur *Mesosaurus* (which lived about 270 million years ago) have been discovered in only two places in the world — the eastern side of South America and the western side of South Africa (as shown in figure 3.56). These continents are now separated by 6600 kilometres of ocean, but the fossil evidence suggests that the continents were once joined.

Fossil evidence also suggests that many of Australia's marsupials originated in South America.

on Resources

eWorkbook Biogeography and flightless birds (ewbk-6624)

assesson Additional automatically marked question sets

3.7 Exercise

learnon

To answer questions online and to receive **immediate feedback** and **sample responses** for every question, go to your learnON title at www.jacplus.com.au.

Select your pathway

LEVEL 1	LEVEL 2	LEVEL 3
Questions	Questions	Questions
1, 3, 5	2, 4, 8	6, 7, 9

Remember and understand

1. State whether the following statements are true or false. Rewrite any false statements to make them true.
   a. Over millions of years, some of Earth's tectonic plates have moved further and further apart, separating what was once a single landmass into the continents that we know today.
   b. Evidence that supports the theory of plate tectonics includes data showing that continents are still moving apart. Australia is moving northwards at the rate of about 7 centimetres every year.
   c. Evidence that supports the theory of plate tectonics includes fossil evidence suggesting that many of Australia's marsupials originated in South America.
   d. The fossil record provides a complete picture of life as it has existed on Earth.
   e. Speciation is the term used to refer to the geographical distribution of species.
   f. Gondwana is the name given to the Southern supercontinent that consisted of the plates that would eventually become South America, Africa, India, Antarctica and Australia.
2. a. Approximately how old is Earth estimated to be?
   b. About how many plates is the Earth's crust thought to be divided into?
3. State the name of the following.
   a. The giant landmass that once made up all of Earth's land surface
   b. The two supercontinents
   c. The supercontinent in which Australia was located
   d. The other continents in the same supercontinent as Australia
4. Describe an example of evidence that the Earth's crust is still moving.

Apply and analyse

5. a. What does biogeography refer to?
   b. Describe the relationship between biogeography and evolution. Use three examples to support this.
6. Biogeography is often used as evidence of evolution for numerous species.
   a. Three species of flightless birds are located in Australia, New Zealand and South America. Which would you expect to be more closely related? Explain your answer.
   b. Explain why biogeography does not provide strong evidence for the evolution of flying birds.
7. SIS a. State the name of the theory proposed by Alfred Wegener.
   b. Describe the relevance of Wegener's theory to that of the theory of plate tectonics.
   c. Research and report on Alfred Wegener and his contributions to our scientific understanding.

Evaluate and create

8. SIS Read the following article and then answer the questions.

FOSSIL FIND JOINS CONTINENTS

A team of researchers from the University of Tasmania has found fossils of a tree in the north-west of the state, estimated to be 35 million years old. At this time, Tasmania was supposedly moving away from Antarctica.

The tree, Fitzroya, is a giant conifer that can grow up to 50 metres high. Today, it is found only in Chile. The discovery is just one more piece of evidence to support the hypothesis that the continents in the Southern Hemisphere were once joined together as the supercontinent Gondwana.

Together with other discoveries made over the last decade, this find lends weight to the view that forests were once growing in places of high latitude where today there is often nothing but pack-ice. It would seem that forests containing a large number of species once thrived in Gondwana.

   a. i. Describe the movement of the location of Chile, Tasmania and Antarctica, using an atlas and the diagrams in this subtopic.
      ii. Does their position on the supercontinent support the claims made by the researchers in the article? Explain.
   b. Suggest why Fitzroya trees aren't found on the Antarctic continent today.

9. SIS Refer to the fossil record and geological timeline (figure 3.51) to answer the following questions.
   a. List the eras from most recent to least recent.
   b. List the periods in the Mesozoic era.
   c. Which period came first, the Cambrian or the Permian?
   d. In which period are we currently living?
   e. Humans are primates. In which era did primates appear?
   f. Dinosaurs became extinct about 65 million years ago. Identify the period and era of this time.
   g. Humans have been blamed for causing the extinction of many other organisms. On the basis of data in the timeline, did they cause the extinction of the dinosaurs? Explain.
   h. Suggest why humans could not have survived 4 billion (4000 million) years ago.
   i. Identify the first life forms to appear.
   j. Identify the most recent life forms to appear.
   k. List the following life forms in order of their appearance: fungi, birds, worms, insects, primates, crustaceans.
   l. Explain the difference between land plants and seed plants.
   m. Suggest a reason for the appearance of seed plants and birds around the same time.
   n. Research and describe why the term *Cambrian explosion* is often associated with the Cambrian period. What occurred during the Cambrian explosion?

Fully worked solutions and sample responses are available on your digital formats.

3.8 Yesterday's plants

LEARNING INTENTION

At the end of this subtopic you will be able to outline the key events in the evolution of plants on our planet.

3.8.1 First findings

Imagine walking along the shores of the primeval oceans and observing the first traces of life on Earth. What would you see?

If you were to observe the first traces of life on Earth, you would see a rich, slimy soup in the primeval oceans. The earliest known traces of life were primitive bacteria, the ancestors of modern-day organisms. Their fossil remains are found in the rock structures (**stromatolites**) they produced 1000 million years ago. These ancient stromatolites, like upside-down ice-cream cones up to 18 metres high and about 10 metres across, loomed above the silent seabed in greenish-white forests that stretched for hundreds of kilometres.

stromatolites layered rock structures formed in shallow water over long periods of time

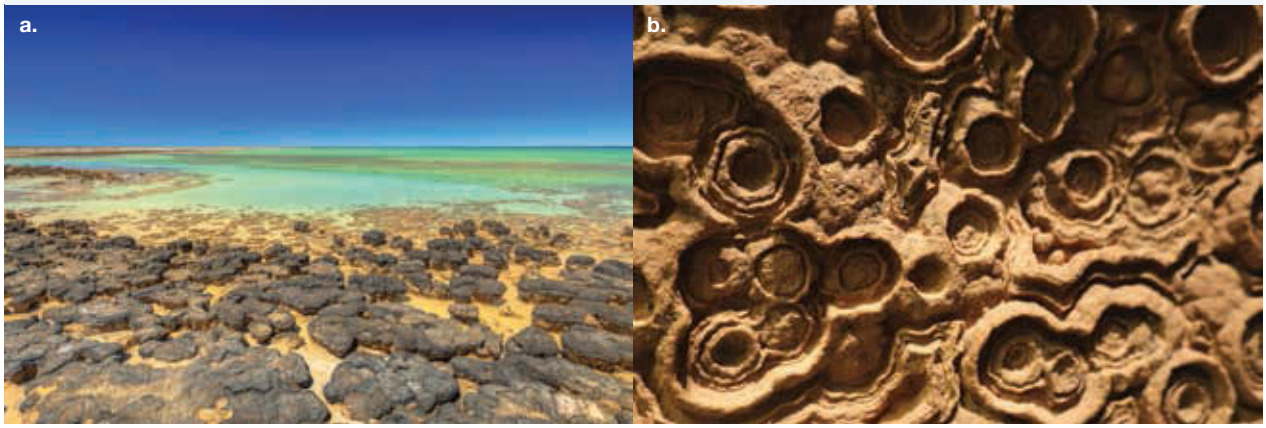

FIGURE 3.57 **a.** Stromatolites at Hamelin Pool in Shark Bay **b.** Close up of stromatolites

3.8.2 Plant evolution

The earliest forms of animal life did not appear until plants were well established. In Australia, this was in the early Cambrian period, which was about 570 million years ago. Much like animals, plants have greatly evolved over time, and new species have been produced as a result of divergent evolution and speciation. Biogeography provides us with evidence of the evolution of plants over time and deepens our understanding of when different plant species first appeared.

FIGURE 3.58 Geological table of plant evolution

Era	Period	Millions of years ago	Plant evolution
Cenozoic	Pleistocene	2	Age of flowering plants
	Pliocene	7	
	Miocene	26	
	Oligocene	38	
	Eocene	54	
	Palaeocene	65	
Mesozoic	Cretaceous	136	Age of gymnosperms
	Jurassic	193	
	Triassic	225	
Palaeozoic	Permian	280	
	Carboniferous	345	Age of ferns and horsetails
	Devonian	395	Age of early land plants
	Silurian	435	
	Ordovician	500	Age of algae
	Cambrian	590	
	Precambrian	600+	New fossils

CASE STUDY: The evolution of plants

Ancient forests

Over 300 million years ago, during the Devonian and Carboniferous periods, plants had developed into a variety of complex forms. Close relatives of the horsetails, club mosses and ferns formed vast ancient forests (refer to figure 3.59). Thick layers of their rotting remains became solidified over time, forming the coal beds found today.

Seeds appear

About 350 million years ago, the first seed-producing plants appeared. **Gymnosperms** were the dominant plants in the Permian, Triassic and Jurassic periods. Gymnosperms such as conifers, cycads and maidenhair trees are living descendants of the first pollen-producing plants.

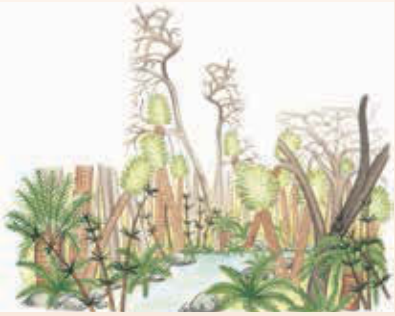

FIGURE 3.59 An illustration of an ancient forest containing horsetails and club mosses 45 metres tall

Blooming flowers

It was during the Cretaceous period, about 135 million years ago when dinosaurs still flourished, that flowering plants appeared. During this period, **angiosperms** or flowering plants became the dominant plants. These plants were closely related to those found today.

Pollen power

Fossilised pollen grains survive for millions of years. By studying ancient pollen, scientists can investigate vegetation that existed in the past. In Australia, the oldest fossil pollen from a flowering plant is from the native holly genus *Ilex*. Millions of years ago, most of the surface of Australia was covered by forests. Over time, Australia gradually became drier. The change in climate resulted in fewer rainforests. Eucalypts, acacias and proteas, with their tough, hard leaves and often woody fruits, were well suited to these dry conditions. Pollen fossil evidence suggests that eucalyptus plants appeared about 30 million years ago.

SCIENCE AS A HUMAN ENDEAVOUR: Plants tell tales of history

The Australian National Herbarium (ANH) contains over six million specimens of plants dating from the earliest days of European exploration. Each specimen has its own story and history documented. This has enabled the ANH to maintain a historical record of over two hundred years of changes to our vegetation.

The records that ANH have kept have also enabled monitoring of the changes in the names given to plants over the last 200 years in Australia. Their plant information system, which is based on 'scientifically verifiable voucher specimens', ensures the 'currency of names' as we continue to find out more about our Australian plants.

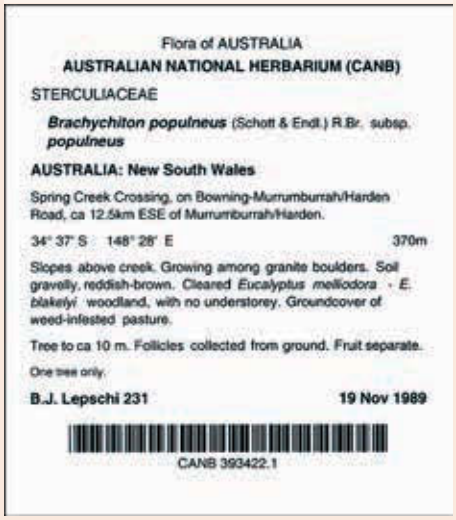

FIGURE 3.60 A label for a plant at the ANH

An example of a label from a plant specimen held at the Australian National Herbarium is shown in figure 3.60. Each label includes the plant names, basic details about where, when and by whom it was collected, and information about the habitat and appearance of the plant. All these details are stored in a database so that they can be managed and made available for research and analysis.

Flora of AUSTRALIA
AUSTRALIAN NATIONAL HERBARIUM (CANB)
STERCULIACEAE
Brachychiton populneus (Schott & Endl.) R.Br. subsp. *populneus*
AUSTRALIA: New South Wales
Spring Creek Crossing, on Bowning-Murrumburrah/Harden Road, ca 12.5km ESE of Murrumburrah/Harden.
34° 37' S 148° 28' E 370m
Slopes above creek. Growing among granite boulders. Soil gravelly, reddish-brown. Cleared *Eucalyptus melliodora* - *E. blakelyi* woodland, with no understorey. Groundcover of weed-infested pasture.
Tree to ca 10 m. Follicles collected from ground. Fruit separate.
One tree only.
B.J. Lepschi 231 19 Nov 1989
CANB 393422.1

ePlants

Data from Australian and New Zealand herbaria are maintained in a database called the Australasian Virtual Herbarium (AVH), which you can search for information about many different plants online. The Australasian Virtual Herbarium is a dynamic project that includes many plans for future developments. Perhaps you will be a part of this project in the future, providing images and descriptions or creating identification tools for future generations.

on Resources

Weblink The Australasian Virtual Herbarium

assesson Additional automatically marked question sets

gymnosperms plants that produce seeds in woody cones

angiosperms plants that have flowers and produce seeds

3.8 Exercise

learnON

To answer questions online and to receive **immediate feedback** and **sample responses** for every question, go to your learnON title at www.jacplus.com.au.

Select your pathway

LEVEL 1	LEVEL 2	LEVEL 3
Questions	Questions	Questions
1, 2, 5	3, 6, 9	4, 7, 8

Remember and understand

1. State whether the following statements are true or false. Rewrite any false statements to make them true.
   a. The earliest forms of plant life did not appear until animals were well established.
   b. Dinosaurs were extinct when the first flowering plants appeared.
   c. Eucalypts, acacias and proteas, with their tough, hard leaves and often woody fruits, were well suited to the dry Australian conditions.
   d. Gymnosperms were the first seed-producing plants.
   e. Conifers are living descendants of the first pollen-producing plants.
2. State when angiosperms became the dominant plants.
3. Describe the relationship between stromatolites and modern-day plants.
4. Describe the characteristics that make eucalypts well suited to the dry Australian environment.

Apply and analyse

5. If a botanist studies plants and a paleontologist studies fossil, what do you think a paleobotanist studies?
6. SIS Use the geological table shown in figure 3.58 to complete the following.
   a. List the plant groups in order of their appearance, from oldest to most recent.
   b. Draw a timeline showing the times when these plant groups dominated the Earth.

Evaluate and create

7. The ginkgo or maidenhair tree is often described as a living fossil. It is descended from trees that date back to the Triassic period, about 200 million years ago.
   a. Investigate how it differs from the other groups of living gymnosperms, such as conifers and cycads.
   b. Describe reasons for the differences.
8. Suggest why no new major plant groups have arisen over the past 130 million years. Explain your response.
9. Outline why flower fossils are very scarce. Propose a reason this is the case.

Fully worked solutions and sample responses are available on your digital formats.

3.9 Fossils

LEARNING INTENTION

At the end of this subtopic you will be able to use fossil evidence to support the theory of evolution.

3.9.1 What are fossils?

To gain insight into what life was like in the past, you need look no further than rocks. Within rocks you may find fossils — evidence of past life. The study of organisms by their fossil remains is called palaeontology.

Fossils can be parts of an organism, such as its bones, teeth, feathers, scales, branches or leaves. They can also be footprints, burrows and other evidence that an organism existed in an area. For example, a dinosaur track has been discovered in the Otway Range in southern Victoria. By observing the footprints in the track, palaeontologists can work out the size, weight and speed of the dinosaur that made them.

Types of fossils

Many different types of fossils are possible. These can be physical fossils (direct evidence such as body fossils) or trace fossils (indirect evidence of an organism's presence). Physical (body) fossils include casts (figure 3.62), imprints (figure 3.63), moulds (figure 3.64), petrified organisms (figure 3.65) and whole organisms that have been frozen (figure 3.66) or trapped in sap or amber (figure 3.67). Trace fossils include footprints (figure 3.68) and coprolite or fossilised dung (figure 3.69).

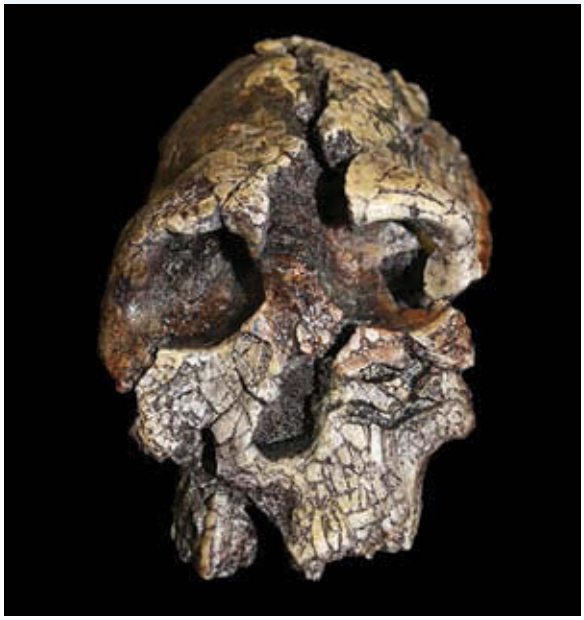

FIGURE 3.61 This skull provides evidence of past life.

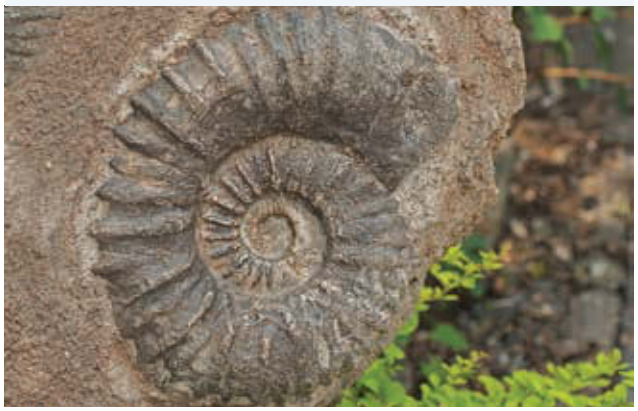

FIGURE 3.62 Cast fossil: a rock with the shape of an organism protruding (sticking out) from it

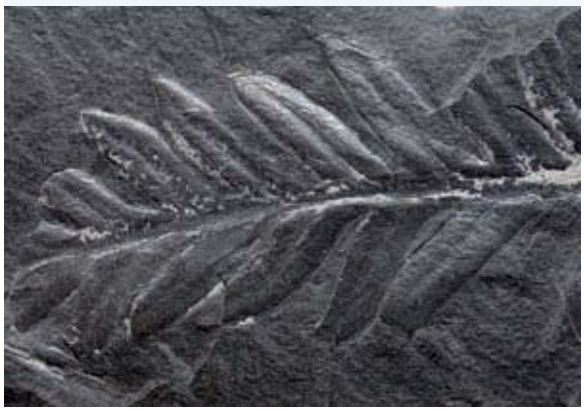

FIGURE 3.63 Carbon imprint fossil: the dark print of an organism that can be seen on a rock

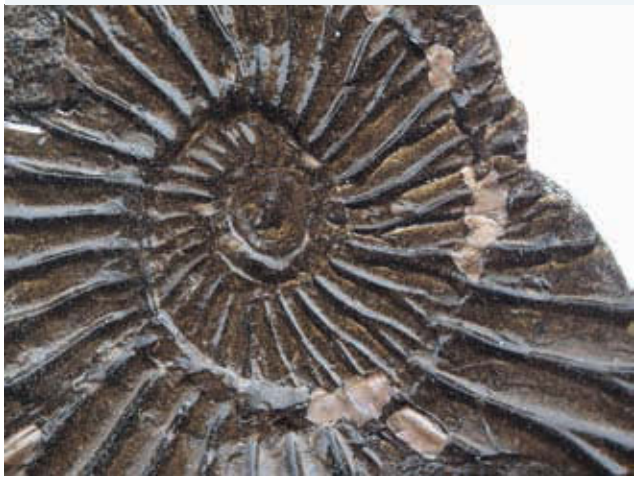

FIGURE 3.64 Mould fossil: a rock that has an impression (hollow) of an organism

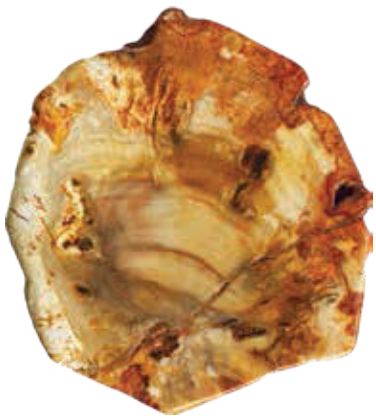

FIGURE 3.65 Petrified fossil: organic material of living things that has been replaced by minerals, such as petrified wood

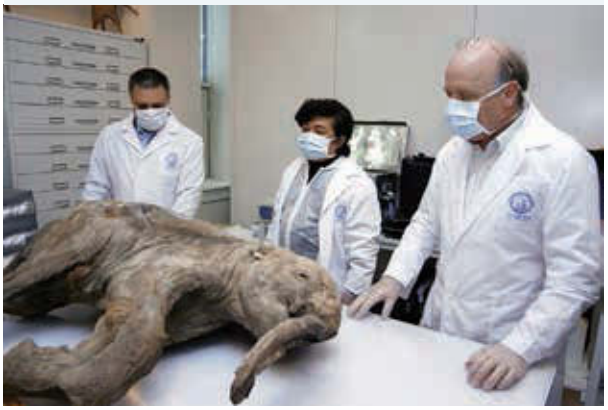

FIGURE 3.66 Whole organism fossil: larger organisms that have been preserved whole by being mummified or frozen, such as this baby mammoth found in 2007 in Siberia

FIGURE 3.67 Amber fossil: parts of plants, insects or other small animals that have been trapped in a clear substance called amber. Amber is petrified tree resin.

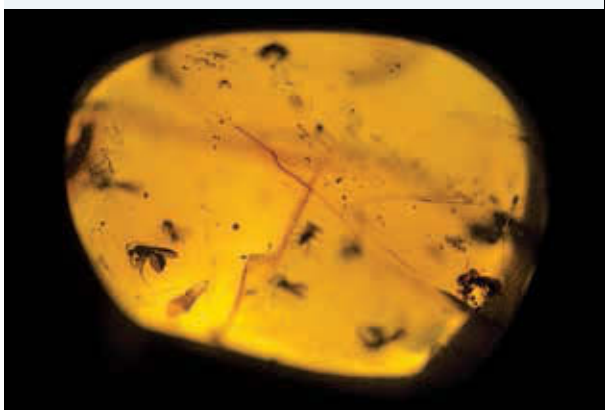

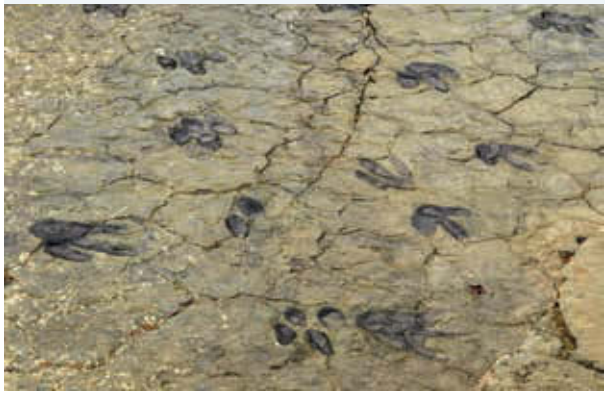

FIGURE 3.68 Footprint fossil: imprints of evidence of past life

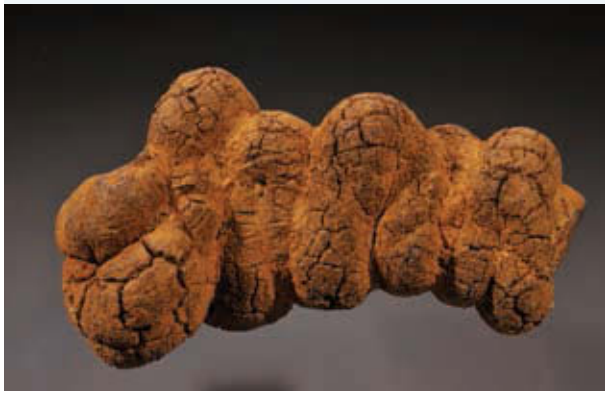

FIGURE 3.69 Fossiled dung (coprolite): evidence that an organism lived in an area

ACTIVITY: Picturing fossils

Use an image search engine to locate images of each of the types of fossils described in this section. Cut and paste the pictures into a Word document. Write a caption for each image. The caption should include the name of the fossilised organism shown in the picture, the location where the fossil was found and the type of fossil (for example, cast).

on Resources

- **Video eLesson** Fossilised dinosaur tracks in mud (eles-2706)
- **Interactivity** Revelation: 'Fossils' (int-1018)
- **Weblink** Digital atlas of ancient life

3.9.2 How are fossils formed?

Fossilisation is a rare event. Usually when an organism dies, microorganisms are involved in its decomposition so that eventually no part of it remains. However, if an organism is covered shortly after its death by dirt, mud, silt or lava (as can happen if it becomes trapped in a mudslide or in the silt at the bottom of the ocean), the microorganisms responsible for decomposition cannot do their job because of the lack of oxygen. Over millions of years, the material covering the dead organism is compressed and turned into rock, preserving the fossil within it.

int-5874

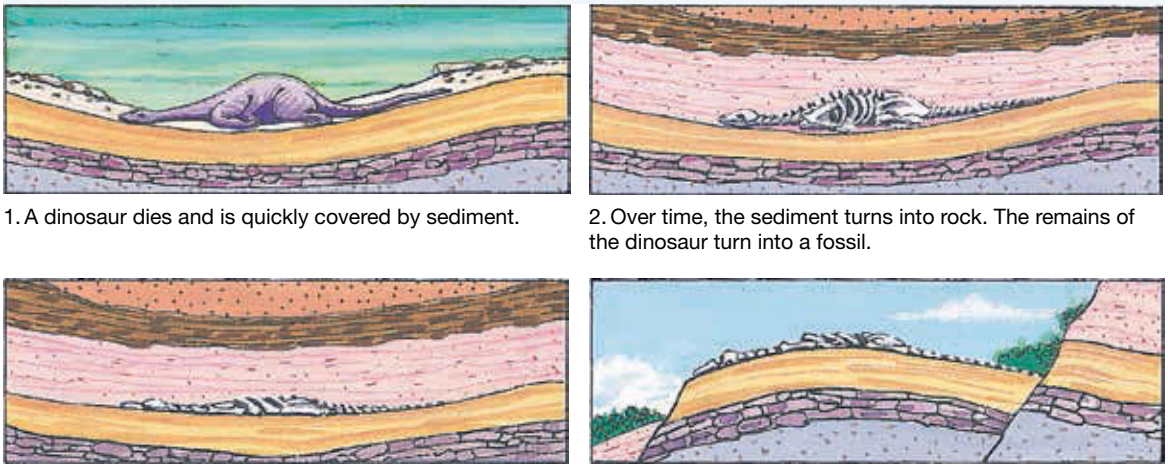

FIGURE 3.70 Fossil formation

1. A dinosaur dies and is quickly covered by sediment.
2. Over time, the sediment turns into rock. The remains of the dinosaur turn into a fossil.
3. The fossil is flattened by the layers of rock.
4. The rock is folded and eroded and the fossil can be seen on the surface.

elog-0753

INVESTIGATION 3.4

Creating casts of leaves

Aim

To make a cast of a leaf fossil

Materials

- leaf
- clay (or plasticine)
- petroleum jelly
- mixed plaster

Method

1. Roll out a rectangular piece of clay and cover it with petroleum jelly.
2. Press a ribbed leaf into the clay to make an impression.
3. Remove the leaf and build some clay walls about 1 centimetre high at the edge of the rectangle.
4. Cover the walls with petroleum jelly and pour in some mixed plaster.
5. When the plaster has set, remove the clay and examine the cast for the leaf impression.

Results

Draw a clear sketch of your cast.

Discussion

1. How is a cast different from a mould?
2. Describe how you might create a mould instead of a cast.
3. Outline two ways in which you may improve this investigation.
4. How does your cast differ from others in your class?

Conclusion

Summarise your findings in this investigation, linking back to the aim.

3.9.3 Dating fossils

The age of fossils is estimated in two main ways. One is called **relative dating** and the other is called **absolute dating**. The key difference between these two types of dating can be outlined using the following analogy:

- If you were to ask me 'What is your **relative age**?', I would reply, 'I am the eldest of three daughters'.
- If you were to ask me 'What is your **absolute age**?', I would tell you I am 16 years old.

Relative dating provides a relative age that provides a comparison only.
Absolute dating provides an absolute age, which is a numeric age.

Relative dating

Relative dating is used to determine the relative age of a fossil. Because the layers of sedimentary rock are usually arranged in the order they were deposited, the most recent layers are near the surface and the older layers are further down. The position or location of a fossil in the strata, or layers, of rock provides an indication of the time in which the animal lived. Relative dating can also provide information about which other species were living at the same time and the order in which they appeared in the area.

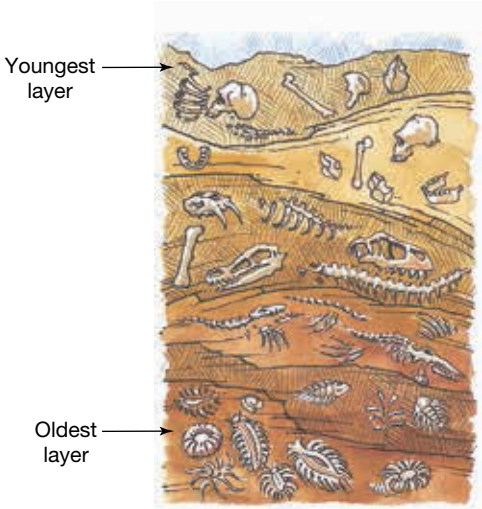

FIGURE 3.71 Fossils can be dated by observing their position in the rock layers.

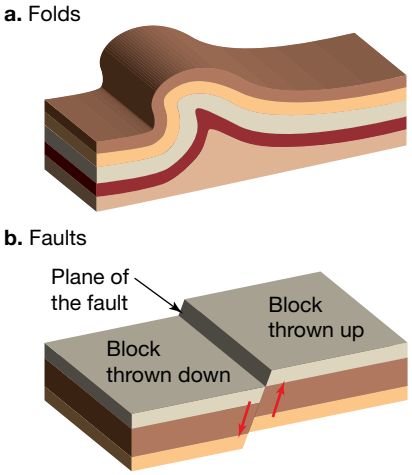

FIGURE 3.72 The formation of folds and faults can cause changes in the rock layers.

relative dating method of dating that determines the age of a rock layer by relating it to another layer using superposition and the fossils contained

absolute dating determining the age of a fossil and the rock in which it is found using the remaining amount of unchanged radioactive carbon

relative age age of a rock compared with the age of another rock

absolute age number of years since the formation of a rock or fossil

fold a layer of rock bent into a curved shape, which occurs when rocks are under pressure from both sides

fault a break in a rock structure causing a sliding movement of the rocks along the break

Interpretation of the relative dating method requires considering the movement of tectonic plates in which the rocks lie. It is possible that a layer (or layers) containing fossils could have been thrust upwards by a sideways force to form a **fold**, or broken and moved apart in opposite vertical directions to form a **fault**.

on Resources

Video eLesson Folds (eles-2707)

Absolute dating

Fossils or the rocks in which they were located can also be dated by various radiometric techniques, which are based on the rate of decay or **half-life** of particular **isotopes**. The half-life of an isotope is the amount of time it takes for its radioactivity to halve. The use of these techniques to determine the absolute age of rocks and fossils is called **radiometric dating**.

Carbon dating is a specific type of radiometric dating and can be used to date fossils up to about 60 000 years old. Most of the carbon contained in living things is carbon-12, but a small amount of the radioactive isotope carbon-14 is also present. Organisms incorporate this into their bodies from the small amount of radioactive carbon dioxide that is naturally present in the air. When an organism dies, the unstable carbon-14 decays, but the carbon-12 does not. The ratio between carbon-12 and carbon-14 can be used to determine the absolute age of the fossil.

Radiometric dating can also be used to determine the age of inorganic materials (materials not containing carbon), such as the rocks surrounding fossils. **Potassium–argon dating** is commonly used to determine the absolute age of ancient rocks. Uranium–lead dating (see figure 3.73) can also determine the age of rocks.

half-life time taken for half the radioactive atoms in a sample to decay; that is, change into atoms of a different element

isotopes atoms of the same element that differ in the number of neutrons in the nucleus

int-5876

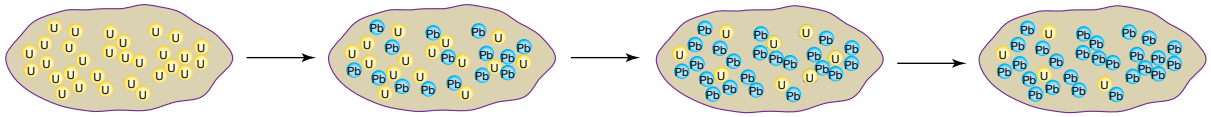

FIGURE 3.73 Over time, the uranium-235 present in rocks decays into lead-207. The half-life of uranium is the amount of time it takes for half the uranium initially present in the rock to decay into lead.

TABLE 3.1 Some radioactive isotopes and their daughter products of decay

Radioactive parent isotope	Daughter product	Half-life (years)	Uses
Carbon-14	Nitrogen-14	5730	Used for dating organic (carbon-based) remains up to about 60 000 years old
Uranium-235	Lead-207	710 000 000	Used for dating igneous rocks containing uranium-based minerals in the range from about 1000 to 1 000 000 years
Potassium-40	Argon-40	1 300 000 000	Used for dating igneous rocks containing potassium-bearing minerals from 500 000 years and older
Rubidium-87	Strontium-87	47 000 000 000	Used to date the most ancient igneous rocks

Note: the longer the half-life of a radioactive isotope, the older the material that can be dated.

on Resources

eWorkbook Ages of fossils (ewbk-6628)

DISCUSSION

a. Investigate the claims of life on Mars (for example, information on the rock sample labelled ALH84001) through newspaper reports and websites.
b. Are you convinced that life once existed on Mars? Justify your response based on your understanding of fossils and radiometric dating, and discuss this with your classmates

radiometric dating a technique in which radioactive substances are used to calculate the age of rocks or dead plants and animals

carbon dating a radiometric dating technique that uses an isotope of carbon-14 to determine the absolute age of fossils

potassium–argon dating a radiometric dating technique based on the measure ratio of potassium-40 to argon-40

3.9.4 Fossils telling tales

The fossil record gives us evidence that species have changed over time. For example, a fossilised skeleton of a bird (*Archaeopteryx*) found in Bavaria has been dated at 150 million years old. It clearly shows feathers, which are a feature of all modern birds; however, it also has dinosaur characteristics such as teeth, claws on its wings and a long, jointed bony tail. From this, scientists have deduced that birds evolved from a dinosaur ancestor. The evolution, or change over time, of other species can also be followed by studying the fossil record.

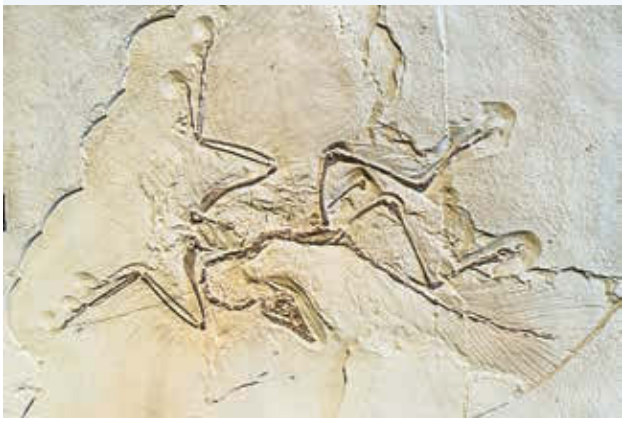

FIGURE 3.74 The fossilised skeleton of *Archaeopteryx*

Horsing around in time

The fossil record gives us evidence of gradual change occurring over time. An example can be seen in fossils of horse species from different times.

Fossils indicate that horses have become taller, their teeth are now better suited to grazing than eating leaves and fruit, and their feet have a single hoof rather than spread-out toes.

Over time, environmental changes have led to different variations having a selective advantage over others. Reduced availability of fruit and leaves but increased availability of tough grasses resulted in selection for teeth better suited to grazing. As forests were replaced by open plains, longer legs and hoofs may have been selected for to provide a better chance of escaping predators.

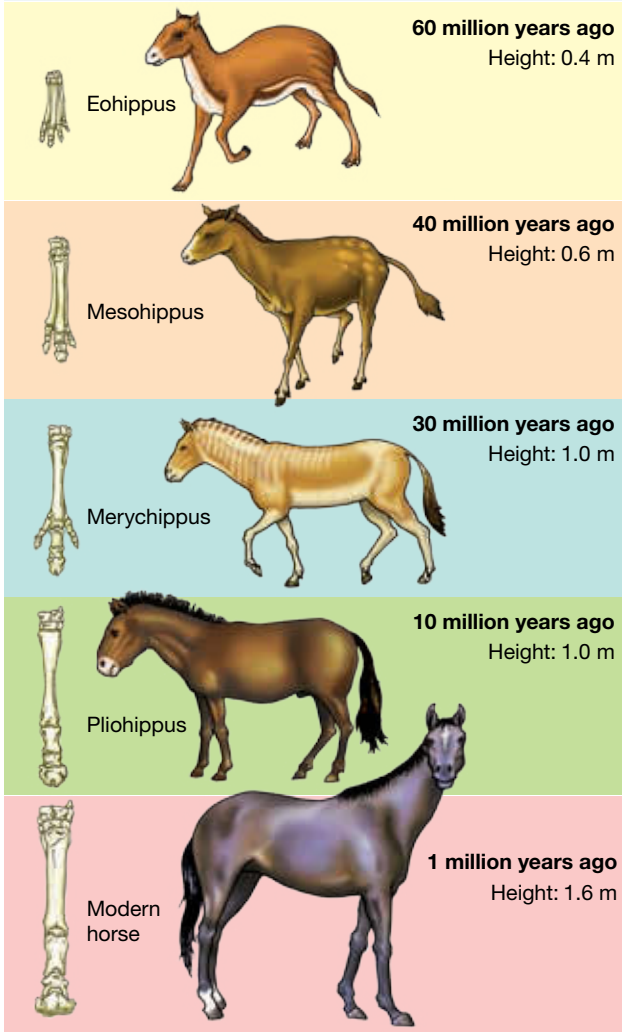

FIGURE 3.75 The evolution of the horse

on Resources

eWorkbook	Fossils (ewbk-6630)
Interactivity	The evolution of the horse (int-5878)
assess on	Additional automatically marked question sets

3.9 Exercise

learnON

To answer questions online and to receive **immediate feedback** and **sample responses** for every question, go to your learnON title at www.jacplus.com.au.

Select your pathway

LEVEL 1	LEVEL 2	LEVEL 3
Questions 1, 2, 4, 8, 13	Questions 3, 5, 6, 10, 11	Questions 7, 9, 12, 14, 15

Remember and understand

1. State whether the following statements are true or false. Rewrite any false statements to make them true.
   a. Fossilisation is a common event.
   b. The formation of folds and faults has no effect on the rock layers.
   c. Fossils are approximately the same age as the layer of rock in which they are found.
   d. The position or location of a fossil in the strata, or layers, of rock gives an indication of the time in which the animals lived.
   e. The half-life of an isotope is the amount of time it takes for half of the nuclei in the sample to undergo radioactive decay.
2. Match the term to its description in the following table.

Term	Description
a. Absolute dating	A. Radiometric techniques used to determine the absolute age of rocks and fossils
b. Carbon dating	B. The type of dating that gives the actual age (plus or minus some error) of a fossil
c. Potassium–argon dating	C. The type of dating that shows that a fossil is younger or older than another fossil
d. Radiometric dating	D. The type of radiometric dating commonly used to determine the absolute age of inorganic materials such as ancient rocks
e. Relative dating	E. The type of radiometric dating used to date fossils up to about 60 000 years old

3. Define the following terms.
   a. Fossil
   b. Palaeontology
   c. Half-life of an isotope
4. State and provide an example of five different types of fossils.
5. a. Describe how fossilisation can occur.
   b. Explain why fossilisation is a rare event.
6. Outline the difference between relative and absolute dating.

Apply and analyse

7. a. State the relationship between carbon dating and radiometric dating.
   b. Describe how carbon dating is used to estimate the age of fossils.
   c. A fossil of an extinct archaic species of human was found in a cave in China. It was thought to be around 20 000 years old. Identify if carbon or potassium–argon dating would be most appropriate for this fossil, and justify your response.
8. Outline the role of geologists and palaeontologists. Why are their roles important in understanding fossils?

9.

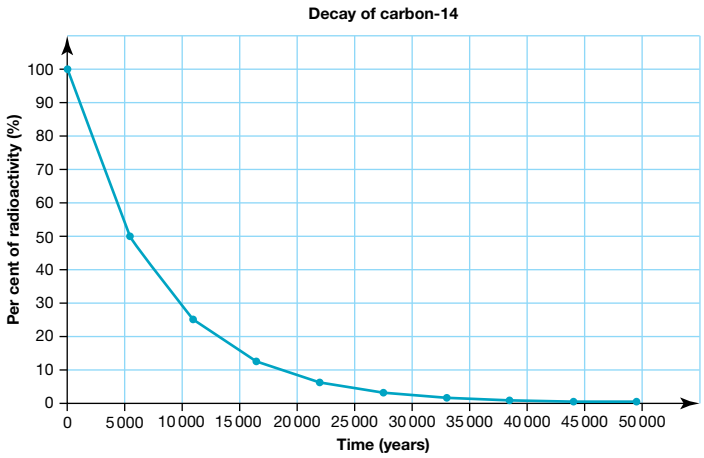

SIS Carefully observe the graph provided showing the decay of carbon-14 and answer the following questions.
   a. Estimate the time taken for the radioactivity of carbon-14 to reduce by 50 per cent.
   b. On the basis of this graph, what is the half-life of carbon-14?
   c. Approximately how much radioactivity will be present at the following?
      i. 10 000 years
      ii. 30 000 years
      iii. 80 000 years

10.

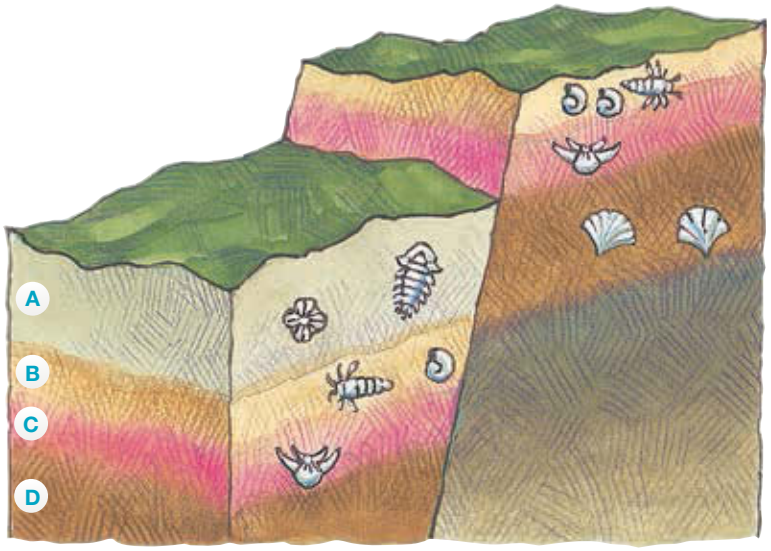

The layers of rock shown in the following

illustration have been disturbed by plate movements.
   a. Was the plate movement caused by folding or faulting?
   b. Which layer contains the youngest fossils? Justify your answer.
   c. Which layer contains the oldest fossils? Justify your answer.

Evaluate and create

11.

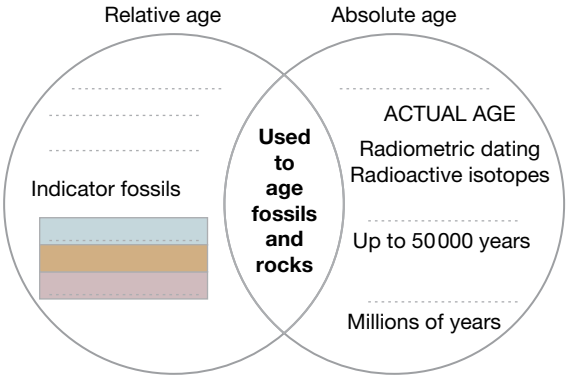

The Venn diagram provided can be used to include some analogies as well as key differences to distinguish the relative age from the absolute age of fossils.

    Copy and complete the Venn diagram using the following terms: order, 16 years old, eldest of three daughters, carbon dating, potassium-argon dating, youngest layer, strata, oldest layer.

12. Australia has a number of great fossil sites. Use the internet and other sources to investigate one of the following fossil sites: Naracoorte, Riversleigh, Bluff Downs, Murgon and Lightning Ridge. Summarise information about the fossil site you have chosen under the following headings.
    a. Why the area is rich in fossils
    b. Examples of fossils that have been found here
    c. Age of the fossils found in this area
    d. Important information revealed by the fossils found in this area
13.

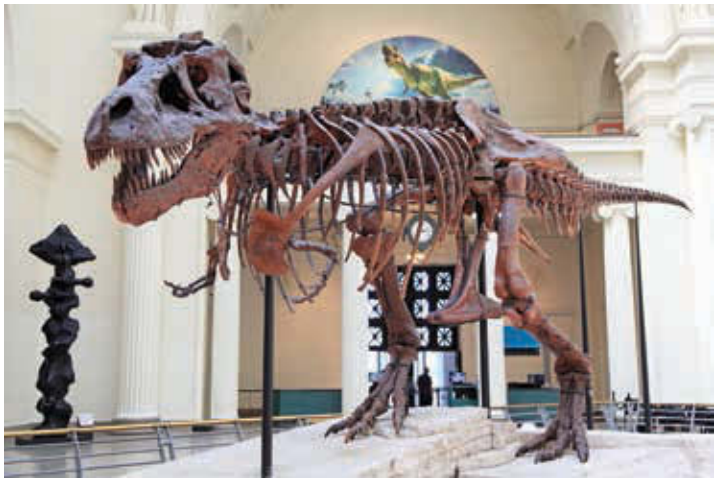

Examine the following picture of the fossilised Saurischian dinosaur.
    a. Write a brief description of the animal, including what it may have eaten and how it may have moved.
    b. Suggest a reason it had so many large openings in its skull.

14.

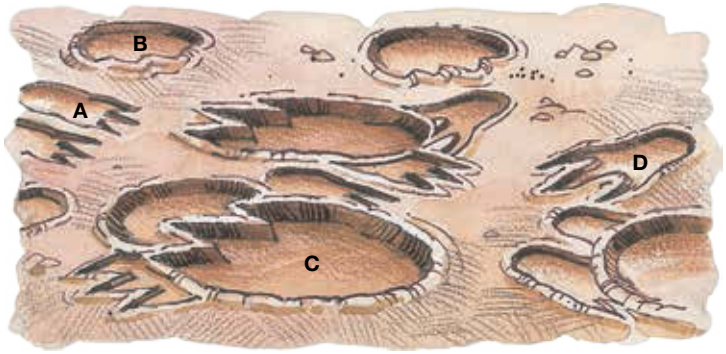

SIS Examine the provided figure of a dinosaur track to determine the following. (Identify the dinosaur(s) in your answers to these questions as A, B, C or D.)
    a. Which dinosaur walked along this track first, and which walked here last?
    b. Which dinosaurs probably walked on two legs, and which probably walked on four?
    c. Which dinosaur hopped?
    d. Which dinosaur was the heaviest?

15. Refer back to figure 3.75 showing the evolution of the horse.
    a. Describe how horses have evolved over the last 60 million years.
    b. What type of horse would have been fittest (in terms of biological fitness) 60 million years ago? Explain your answer.
    c. What type of horse would have been fittest one million years ago? Explain your answer.
    d. Horse breeders pay large sums of money to have prize-winning racehorses breed with the mares in their stables. The fastest horses are flown around the world for breeding purposes. It is also possible to collect and freeze sperm from successful competition horses. This sperm can be used to impregnate many mares. Explain how this might affect the evolution of the horse. How might horses look in another million years?

Fully worked solutions and sample responses are available on your digital formats.

3.10 More evidence for evolution

LEARNING INTENTION

At the end of this subtopic you will be able to use comparative anatomy, comparative embryology and molecular biology evidence to support the theory of evolution.

3.10.1 More evidence for evolution

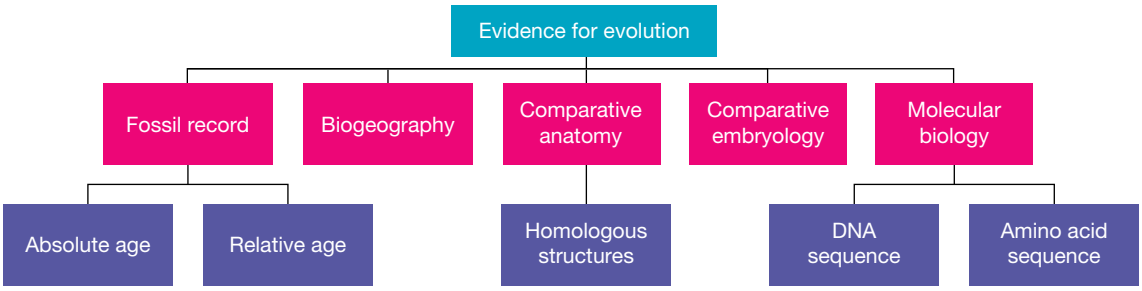

FIGURE 3.76 Examples of different evidence for evolution

A variety of evidence supports the theory of evolution. Biogeography and the fossil record have been addressed earlier in this topic, in subtopics 3.7 and 3.9. This subtopic focuses on three other examples of evidence — **comparative anatomy**, **comparative embryology** and **molecular biology**.

3.10.2 Comparative anatomy

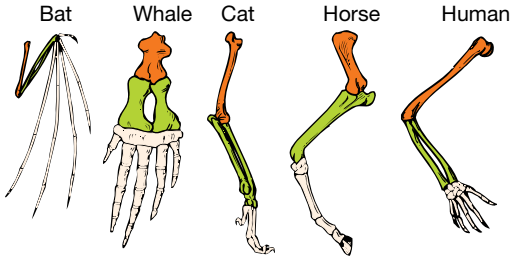

FIGURE 3.77 These structures have the same basic structure since they are all derived from a vertebrate forelimb. Do they have identical functions?

The forearms of vertebrates (such as mammals, amphibians, reptiles and birds) are remarkably similar in structure. Each, however, is used for a different function, such as swimming, walking or flying. The structure of the vertebrate forearm (also referred to as the pentadactyl limb) can be traced back to the fin of a fossilised fish from which amphibians are thought to have evolved.

Homologous structures

Similarity in characteristics that result from common ancestry is known as **homology**. Anatomical signs of evolution such as the similar forearms of mammals are called homologous structures, and these provide evidence for divergent evolution.

For example, in figure 3.77, you can see that each limb has a similar number of bones arranged in the same basic pattern. Even though their functions are different, the similarity of basic structure still exists.

Vestigial structures

Vestigial structures are structures that no longer serve a purpose in an organism, but are remnants from ancestral species in which the structure had an important function.

These provide evidence of evolution in a similar way to homologous structures, showing common ancestry and evidence of divergent evolution.

comparative anatomy exploring similarities and differences in the anatomical structures of various species

comparative embryology exploring similarities and differences between embryos of various species

molecular biology the study of the structure and composition of molecules within a cell

homology similar characteristics that result from common ancestry

vestigial structures structures with no apparent function that are remnants from a past ancestor

Some examples of vestigial structures include the following:

- the hip bone present in whales
- the palmaris longus muscle present in the wrists of some humans (remnants of a muscle that used to assist our tree-climbing ancestors)
- nipples in human males
- the wings of flightless birds.

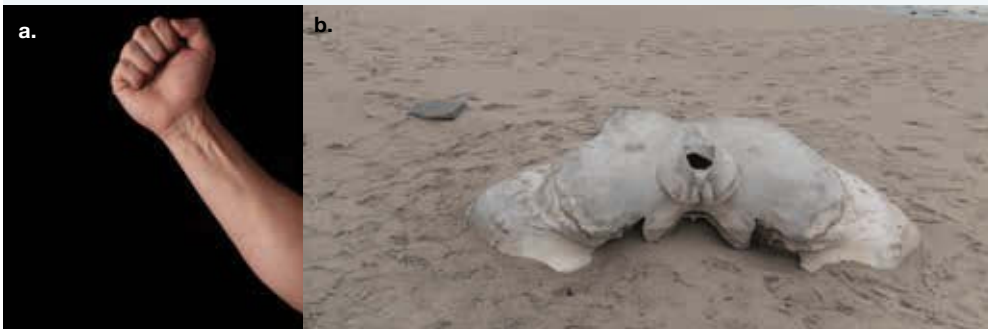

FIGURE 3.78 The **a.** palmaris longus muscle and **b.** hip bone of a whale no longer serve a purpose, but are remnants from ancestral species.

ACTIVITY: Testing for the palmaris longus muscle

Touch your thumb and little finger together, with your inner wrist facing towards you. Flex your wrist. Do you have the palmaris longus muscle? Compare this with others in your class.

Test your other hand. Do you have the muscle in this wrist? Some individuals have it in both wrists, some have it in one and others have do not have this muscle at all!

3.10.3 Comparative embryology

Organisms that go through similar stages in their embryonic development do so because they have evolved from a common ancestor.

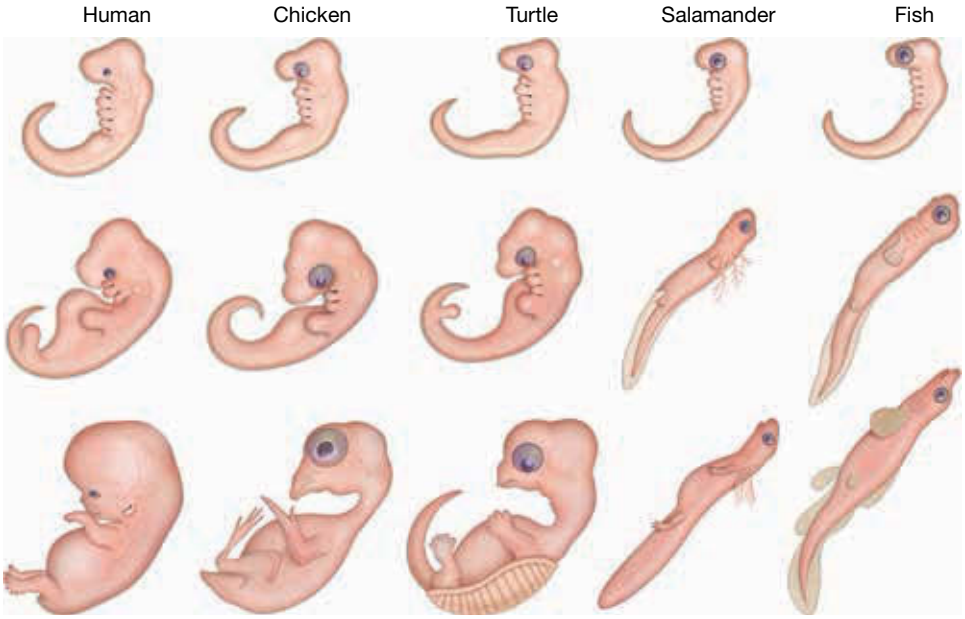

FIGURE 3.79 Examples of embryonic stages of different organisms

During the early stages of development, the human embryo and the embryos of other animals appear to be quite similar (as seen in figure 3.79). For example, the embryos of fish, amphibians, reptiles, birds and mammals all initially have gill slits. As the embryos develop further, the gill slits disappear in all but fish. It is thought that gill slits are a characteristic that all these animals once shared with a common ancestor.

3.10.4 Molecular biology

How amazing is it that all living things share the same overall genetic coding system? Although the nucleotide sequences in their DNA may vary, the 'language' used and the rules to read it are the same. This commonality had enabled genetic engineers to cut DNA out of one organism and paste it into another. By doing this, they have been able to get an organism to make a protein that they previously could not.

We can use this concept of a universal genetic code to determine the evolutionary relationships between species. Similarities and differences between their DNA sequences and amino acid sequences in proteins can be used to determine how closely they are related and to estimate when they shared a common ancestor.

Proteins are universally important chemicals that are essential to the survival of organisms. In topic 2, we looked at the coding and synthesis of proteins (see subtopic 2.4 and figure 3.80).

The genetic message to make proteins is stored in DNA. A section of the DNA (gene) is transcribed into messenger RNA (mRNA), which is then translated into proteins. Each of the DNA triplets and mRNA codons code for a specific amino acid, and the sequence of the nucleotides determines the sequence of the amino acids that will make up a specific protein.

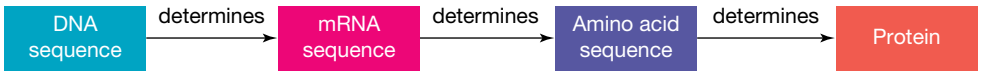

FIGURE 3.80 Reviewing how DNA sequence are used to code for proteins

DNA sequences

By comparing the DNA sequences, we can determine the relatedness with species and observe how DNA has changed over time. DNA can be obtained not only from living organisms, but often also from fossilised remains.

DNA sequences have been described as 'documents of evolutionary history'. Comparisons of DNA from different species may be made through:

- direct comparison of DNA base sequences
- comparing whole genomes
- DNA hybridisation.

DNA molecules consist of a series of nucleotides containing nitrogenous bases that form a base sequence (a combination of A, C, G and T). We can predict that species with a more recent common ancestor have more similarity in their base sequences.

Comparing DNA base sequences

Comparisons can be performed using DNA sequencing, which was outlined in topic 2 (refer to section 2.6.2). The process of sequencing is automated and is completed using instruments known as DNA sequencers.

TABLE 3.2 A section of DNA, in which comparisons are made to humans. Based on this sequence, it can be assumed that Species A is more closely related to humans than species D.

Human	A	C	G	G	T	T	C	A	G
Species A	A	C	G	C	T	T	C	A	G
Species B	A	C	G	C	T	T	C	T	G
Species C	T	C	G	C	T	T	C	T	G
Species D	T	C	G	C	T	T	C	T	A

Comparing whole genomes

Sometimes comparing just a small section of DNA does not give a full understanding of the evolutionary history of species. Therefore, comparing the entire genome can be more useful. This can be performed through exploring the number of shared genes between species, and not just within a DNA sequence.

DNA hybridisation

Another technique that can be used is **DNA hybridisation**. While less commonly used in recent years (due to the advancement of technologies in DNA sequencing), it is an easy way to compare similarities between species. DNA hybridisation is a technique that can be used to compare DNA sequences in different species to determine how closely related they are.

int-5880

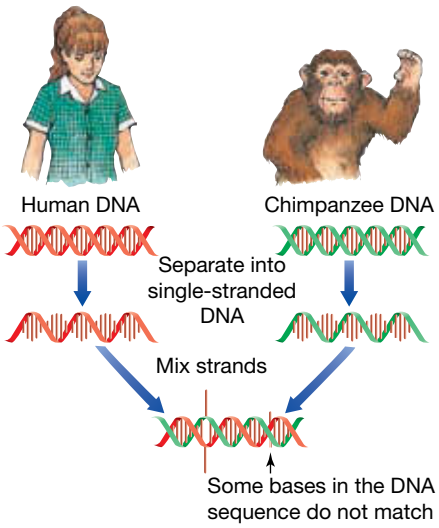

FIGURE 3.81 The process involved in DNA hybridisation.

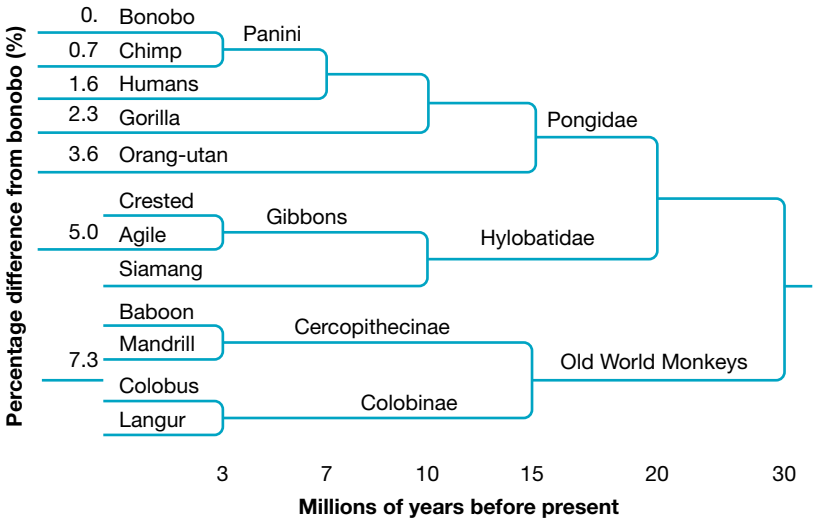

FIGURE 3.82 Phylogenetic tree showing the genetic change over time (millions of years) among the primates. Each of the branches shows when a species diverged from a common ancestor.

The tree diagram in figure 3.82 illustrates the inferred evolutionary relationships within a group of primates, based on DNA hybridisation. Which primate is most closely related to humans and which is least closely related?

DNA hybridisation a technique that can be used to compare the DNA in different species to determine how closely related they are

Amino acid sequences

As mentioned earlier, the specific protein produced by organisms depends on the sequence of nucleotides in the DNA (DNA sequence) in a gene. A change in the DNA sequence may lead to a change in the type and sequence of amino acids in the protein produced. This idea is used when comparing the amino acid sequences of specific proteins in organisms.

Cytochrome *c* is a common protein used to determine evolutionary relationships. It is involved in the conversion of energy into a form the cell can use during cellular respiration. This protein is found in many species, but different species have slightly or significantly different versions of this protein. Although a part of the cytochrome molecule maintains a specific shape, over time other parts of the molecule have mutated. The graph shown in figure 3.83 provides an example of the number of differences in the amino acid sequence of cytochrome *c* in various vertebrates.

Another example of comparing amino acid sequences is shown in figure 3.84.

FIGURE 3.83 The amino acids in cytochrome *c* differ between different organisms.

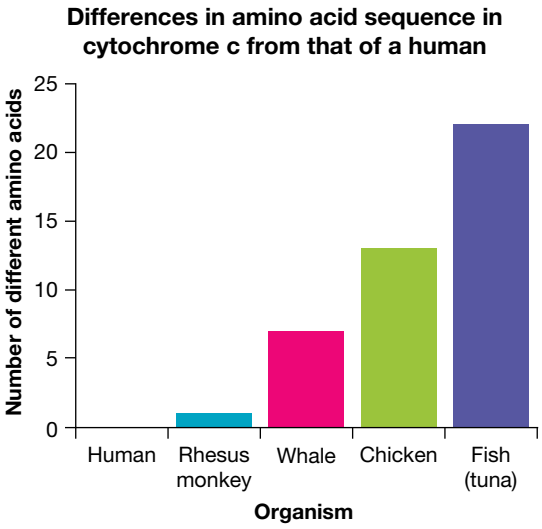

FIGURE 3.84 Comparing amino acid sequences between different species. Each letter represents an amino acid (for example, H is histadine and V is valine).

```
honeycreepers (10) ...CRDVQFGWLIRNLHANGASFFFICIYLHIGRGIYYGSYLNK--ETWNIGVILLLTLMATAFVGYVLPWGQMSFWG...
song sparrow       ...CRDVQFGWLIRNLHANGASFFFICIYLHIGRGIYYGSYLNK--ETWNVGIILLLALMATAFVGYVLPWGQMSFWG...
Gough Island finch ...CRDVQFGWLIRNIHANGASFFFICIYLHIGRGLYYGSYLYK--ETWNVGVILLLTLMATAFVGYVLPWGQMSFWG...
deer mouse         ...CRDVNYGWLIRYMHANGASMFFICLFLHVGRGMYYGSYTFT--ETWNIGIVLLFAVMATAFMGYVLPWGQMSFWG...
Asiatic black bear ...CRDVHYGWIIRYMHANGASMFFICLFMHVGRGLYYGSYLLS--ETWNIGIILLFTVMATAFMGYVLPWGQMSFWG...
bogue (a fish)     ...CRDVNYGWLIRNLHANGASFFFICIYLHIGRGLYYGSYLYK--ETWNIGVVLLLLVMGTAFVGYVLPWGQMSFWG...
human              ...TRDVNYGWIIRYLHANGASMFFICLFLHIGRGLYYGSFLYS--ETWNIGIILLLATMATAFMGYVLPWGQMSFWG...
thale cress (a plant) ...MRDVEGGWLLRYMHANGASMFLIVVYLHIFRGLYHASYSSPREFVWCLGVVIFLLMIVTAFIGYVLPWGQMSFWG...
baboon louse       ...ETDVMNGWMVRSIHANGASWFFIMLYSHIFRGLWVSSFTQP--LVWLSGVIILFLSMATAFLGYVLPWGQMSFWG...
baker's yeast      ...MRDVHNGYILRYLHANGASFFFMVMFMHMAKGLYYGSYRSPRVTLWNVGVIIFTLTIATAFLGYCCVYGQMSHWG...
```

SCIENCE AS A HUMAN ENDEAVOUR: The molecular clock

In 1966, biochemists Vincent M. Sarich and Allan Wilson noticed that changes in the amino acid sequences of particular proteins in related species appeared to occur at a steady rate. They found more amino acid sequence differences the longer that two species had existed separately. From these observations, the concept of the **molecular clock** arose.

The molecular clock concept uses the known rate of amino acid changes (through mutation) and the number of differences in the amino acid sequences of two species to estimate the time since the species diverged. Based on their analysis of immunological proteins, Sarich and Wilson concluded that humans and African apes shared a common ancestor a lot later (no more than five million years ago) than was suggested by palaeontologists (who suggested 15 to 25 million years ago).

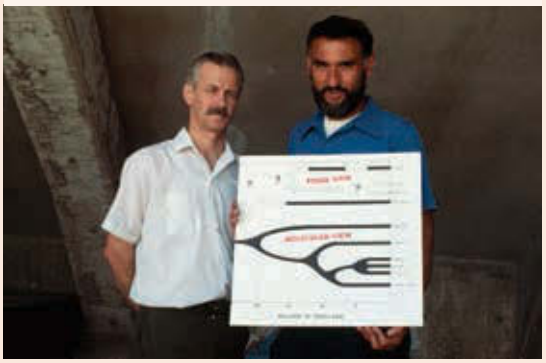

FIGURE 3.85 Vincent M. Sarich and Allan Wilson

molecular clock a technique that uses known mutation rates of biomolecules to determine the time two species diverged

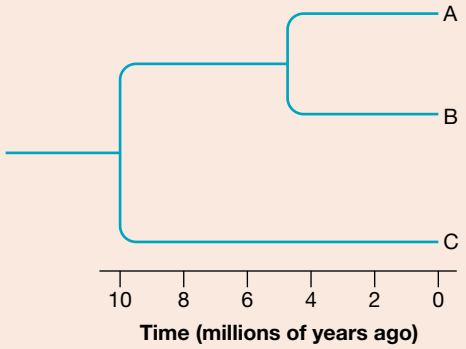

FIGURE 3.86 The molecular clock concept suggests, on the basis of amino acid sequence differences, species A and B are more closely related than A and C, or B and C. It also suggests that species A and B diverged from a common ancestor just over 4 million years ago and that species A, B and C shared a common ancestor about 10 million years ago.

on Resources

eWorkbook	Evidence of evolution (ewbk-6595)
Interactivity	Homologous structures (int-5879)
Weblinks	Human evolution: Turning back the clock Interactive phylogenetic tree
assesson	Additional automatically marked question sets

3.10 Exercise

learnon

To answer questions online and to receive **immediate feedback** and **sample responses** for every question, go to your learnON title at www.jacplus.com.au.

Select your pathway

LEVEL 1	LEVEL 2	LEVEL 3
Questions	Questions	Questions
1, 2, 6, 10	3, 5, 8, 11	4, 7, 9, 12, 13

Remember and understand

1. State whether the following statements are true or false. Rewrite any false statements to make them true.
   a. The forearms of mammals, amphibians, reptiles and birds are remarkably similar in structure due to their common ancestry.
   b. The term *homologous structures* is used for anatomical signs of evolution, such as similar forearms in mammals.
   c. Organisms that go through similar stages in their embryonic development are not closely related.
   d. The more closely related organisms are, the less similar their DNA sequences.
   e. A change in the DNA sequence may lead to a change in the type and sequence of amino acids in the protein produced.
   f. The concept of the molecular clock arose from observations that changes in the amino acid sequences of particular proteins in related species appear to occur at a steady rate.
2. List five types of evidence that support the theory of evolution.
3. a. Define the following terms.
      i. Homology
      ii. Homologous structures
   b. Provide an example of a homologous structure.

4. Describe how the following can be used as a source of evidence for evolution.
   a. Homologous structures
   b. Comparative embryology
   c. DNA sequences
   d. Amino acid sequences
5. What is DNA hybridisation and why is it useful?

Apply and analyse

6. Describe the link between proteins, amino acids, DNA and evolution.
7. a. Explain the purpose of the molecular clock.
   b. Identify two limitations of a molecular clock.
8. SIS The phylogenetic tree shown in figure 3.82 shows the inferred evolutionary relationship between primates based on their DNA.
   a. MC Identify which of the following species is most closely related to bonobos.
      A. Baboon
      B. Chimp
      C. Gorilla
      D. Human
   b. MC Identify how long ago humans and chimps shared a common ancestor.
      A. About 3 million years ago
      B. About 7 million years ago
      C. About 10 million years ago
      D. About 15 million years ago
   c. Identify whether humans are more closely related to chimps or gorillas.
   d. Identify whether humans or baboons are more closely related to orang-utans or mandrills.
   e. MC Identify how long ago humans and baboons shared a common ancestor.
      A. About 3 million years ago
      B. About 10 million years ago
      C. About 20 million years ago
      D. About 30 million years ago
9. SIS Select one of the following topics to research and report on. Provide examples in your response.
   - What is the pentadactyl limb and how is it relevant as evidence for evolution?
   - What is the difference between homologous structures and analogous structures?
   - What vestigial structures are found in humans others than those already mentioned in the subtopic?

Evaluate and create

10. a. Select a time period from the past and describe characteristics of its environment.
    b. Which traits or features would have given an organism increased chances of survival during your chosen time?
    c. Would these features still be an advantage in modern times? Justify your response.
11. SIS Examine the data in the following table and then answer the questions.

TABLE DNA differences among closely related species

Species tested against human DNA	Percentage difference
Human	–
Gorilla	1.8
Green monkey	9.5
Orang-utan	3.6
Chimpanzee	1.4
Capuchin monkey	15.8
Gibbon	5.3

    a. Reorder the information so that the species are arranged from the most to the least related to humans.
    b. Which species is most closely related to humans?
    c. Which species is the least related to humans?
    d. Use the information in the table to construct a flowchart, graph or diagram to show the likely relationship between the seven listed species.
12. SIS Examine the following table showing the DNA sequence from part of a haemoglobin gene from four different mammalian species.
    a. T, G, C and A represent nitrogenous bases. Are these the same four bases in DNA in all other species?
    b. In terms of the first 11 nitrogenous bases, which mammalian species is most similar to humans?

TABLE A comparison of the DNA sequence in four different species

Species	DNA sequence
Human	TGACAAGAACA - GTTAGAG - TGTCCGAGGACCAACAGATGGGTACCTGGGTCCCAAGAAACTG
Orangutan	TCACGAGAACA - GTTAGAG - TGTCCGAGGACCAACAGATGGGTACCTGGGTCTCCAAGAAACTG
Rhesus monkey	TGACGAGAACA A GTTAGAG - TGTCCGAGGACCAACAGATGGGTACCTGGGTCTCCAAGAAACTG
Rabbit	TGGTGATAACA A GACAGAG A TATCCGAGGACCAGCAGATAGGAACCTGGGTCTCTAAGAAGCTA

Differences between the human DNA sequence and those of other species are shown by coloured letters. The dash (-) is used to keep the sequences alligned.

c. In terms of the first 11 nitrogenous bases, which mammalian species is least similar to humans?
d. On the basis of the data in the table, rank these species in terms of how long ago they may have shared a common ancestor with humans.
e. Suggest how these differences in the sequence of nitrogenous bases in DNA may have arisen.

13. Cytochrome *c* is known primarily for its function in mitochondria and its involvement in ATP synthesis. Scientists are also researching its involvement in the process of programmed cell death (apoptosis) and to determine evolutionary relationships.
    a. Investigate the structure and functions of cytochrome *c*.
    b. Draw a clear diagram of a cytochrome *c* protein.

Fully worked solutions and sample responses are available on your digital formats.

3.11 Origin of whose species?

LEARNING INTENTION

At the end of this subtopic you will be able to explain where our species *Homo sapiens* fits within the classification system, and some features of several extinct hominins.

3.11.1 Ancestral storytelling?

Who were our ancestors? What did they look like? How much of who we are now is similar to them? Scientists offer differing views on the answers of these questions. Theories are also modified — or new theories proposed — as discoveries provide clues to the puzzle of our ancestral heritage.

Jean M. Auel (1936–) is the author of a series of novels that are set back in the time of our ancestors. Her stories have become famous for both her storytelling skills and her meticulous research. The following excerpt is from her renowned book *Clan of the Cave Bear* (first published in 1980 and made into a movie in 1986). It refers to the Clan, who are Neanderthals, and Ayla, a Cro-Magnon or early modern human.

> Ayla examined her son again, trying to remember the reflection of herself. My forehead bulges out like that, she thought, reaching up to touch her face. And that bone under his mouth, I've got one too. But, he's got brow ridges, and I don't. Clan people have brow ridges. If I'm different, why shouldn't my baby be different? He should look like me, shouldn't he? He does a little, but he looks a little like Clan babies, too. He looks like both. I wasn't born to the Clan, but my baby was, only he looks like me and them, like both mixed together.
>
> *Source: The Clan of the Cave Bear* by Jean M. Auel

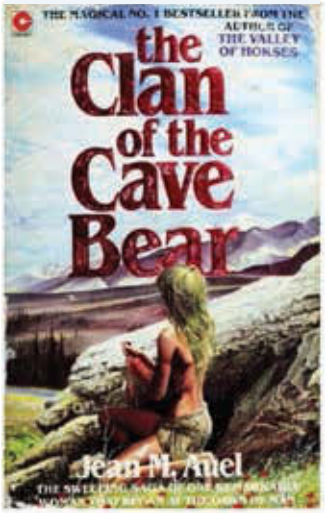

FIGURE 3.87 The cover of *Clan of the Cave Bear*

3.11.2 Changing views

Many alternative cultural and religious views are offered as to the origin of life and where humans fit into it. The current scientific view is based on Darwin's and Wallace's theory of evolution of species by natural selection. Once accepted, this theory changed the way many viewed the origin of life and its diversity on our planet.

SCIENCE AS A HUMAN ENDEAVOUR: Where do humans fit in?

Until relatively recently, in western cultures, life on Earth was considered as unchanging and due to the unrelated products of special creation. It is no surprise that the theory of evolution caused such outrage.

As discussed in subtopic 3.4, in 1858, Alfred Wallace sent a letter to Charles Darwin that summarised his own independently constructed theory of evolution. This finally prompted Darwin to publish his own controversial theory of evolution in *On the Origin of Species* later that year. This publication resulted in the beginning of many heated debates about where humans fit into the pattern of life on Earth. (Refer to subtopic 3.4 for more on the development of this theory and its impact.)

Darwin published *The Descent of Man* in 1871. In this book, he suggested that humans and other species on Earth were related. At the time, this idea was met with outrage and disbelief. Just over a hundred years later, we have biochemical evidence to support Darwin. DNA sequencing has shown that the DNA in humans and chimpanzees differs by only about 1 per cent! There are also shared patterns of relatedness with other primates and organisms from other levels of classification.

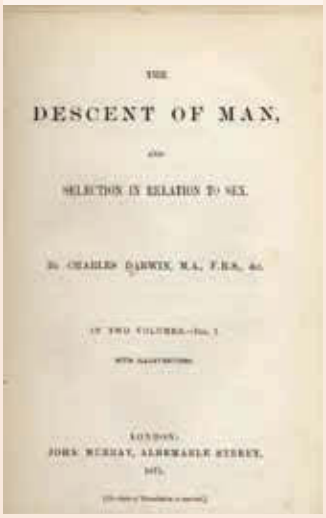

FIGURE 3.88 Charles Darwin's *The Descent of Man* from 1871

3.11.3 Humans are primates

Humans did not evolve from apes or monkeys. Evidence suggests, however, that we do share a common ancestor. Humans, orang-utans, gorillas and chimpanzees all belong to the primate order of classification.

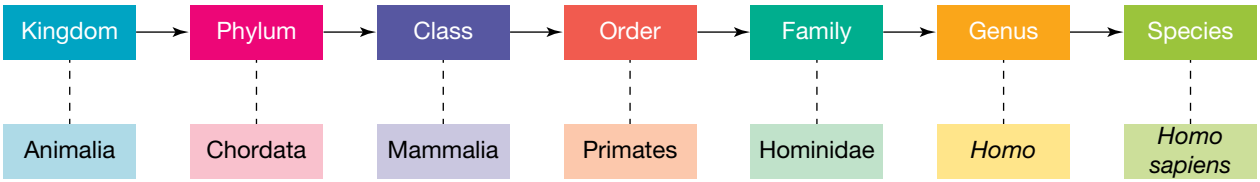

FIGURE 3.89 Where humans fit into the classification system

Primates are placental mammals, and many of their features (as shown in figure 3.91) relate to their ancestors having an arboreal (tree-dwelling) lifestyle. For example:

- primate hands (and sometimes feet) are able to grasp and manipulate objects using their five digits
- they have a prehensile thumb or toe
- they have nails instead of claws
- most also rely more on sight than smell. This is why their faces are flatter than many other types of mammals; their forward-facing eyes enable stereoscopic vision.
- unlike many other groups of mammals, they have colour vision so they are able to detect when particular foods may be ready to eat
- their teeth allow for a varied diet.

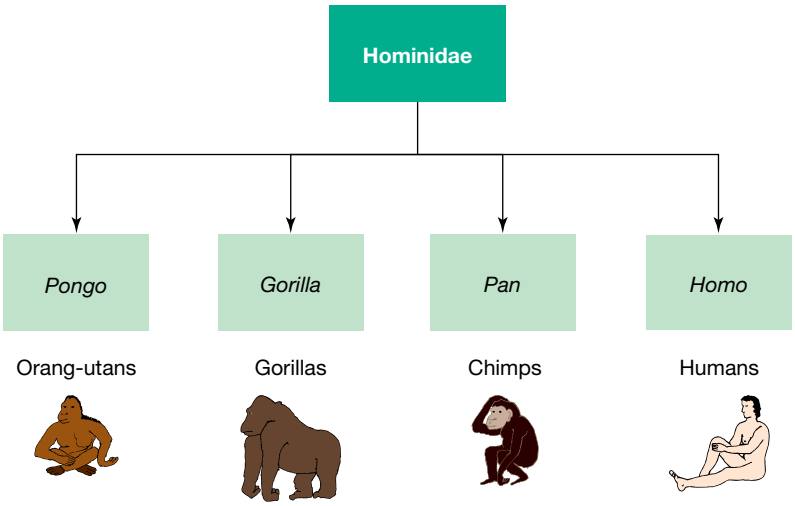

FIGURE 3.90 Who else is in our family?

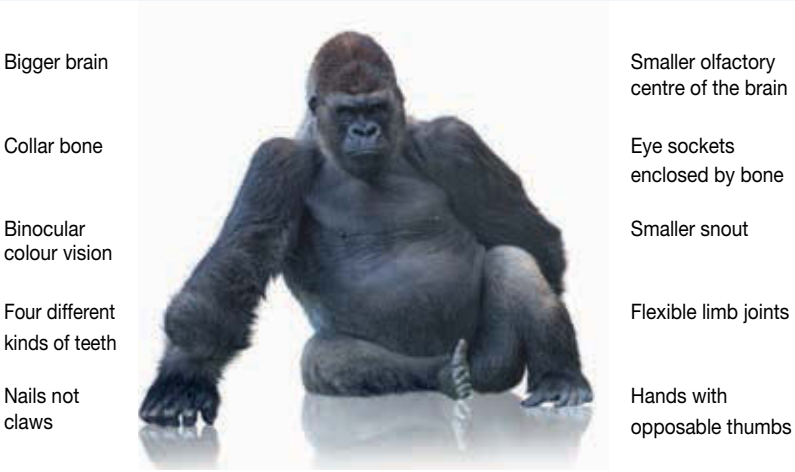

FIGURE 3.91 Primates possess features that gave their tree-dwelling ancestors a selective advantage.

3.11.4 The missing link?

Once Darwin's theory of evolution became more widely accepted, one of the next questions was where the missing link is between humans and apes. Research and discoveries suggest that, rather than one missing link, our history has many different ancestral species. Figures 3.92 and 3.93 provide examples of some important fossil finds. While these have helped us to discover parts of the jigsaw that make up our evolutionary history, considerable debate continues about how these pieces fit together.

The variety of interpretations of fossilised skulls and other parts has led to the development of different theories and timelines to describe the evolutionary relationships between humans and our erect walking ancestors. Scottish doctor Robert Broom (1866–1951) made important fossil discoveries. One of these was of this famous *Australopithecus africanus* fossil, known as Mrs Ples. *Australopithecus* was genus that existed before the *Homo* genus.

FIGURE 3.92 *Australopithecus africanus* fossil

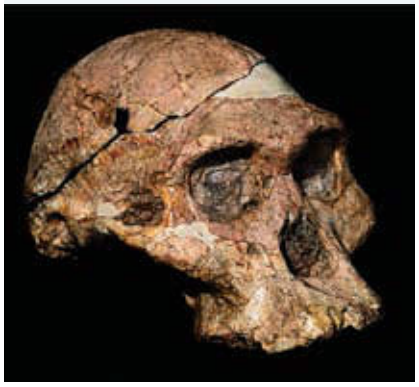

FIGURE 3.93 Different hominin species over time. Hominins are humans and their upright walking ancestors

Australopithecus afarensis **Temporal range:** 3 900 000–2 900 000 years ago **Located:** Africa **Known for being:** First species classified as hominin and with both ape and human characteristics. **Alias:** Lucy	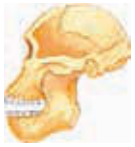
Homo habilis **Temporal range:** 2 500 000–1 600 000 years ago **Located:** South and East Africa **Known for being:** First member of genus *Homo* and first species to use stone tools. **Alias:** Handy man	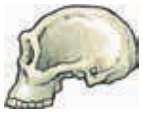
Homo erectus **Temporal range:** 1 800 000–50 000 years ago **Located:** Africa, Asia and parts of Europe **Known for:** Walking upright. First species thought to migrate out of Africa. **Alias:** Upright man, Java Man (Indonesia), Peking Man (China)	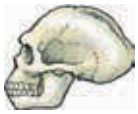
Homo floresiensis **Temporal range:** 100 000–12 000 years ago **Located:** Indonesia **Known for:** Their small size and combination of cranial features resembling *Homo erectus* and *Homo sapiens.* **Alias:** The hobbit	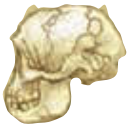
Homo neanderthalensis **Temporal range:** 200 000–28 000 years ago **Located:** Europe and western Asia **Known for:** Being well adapted to very cold climates and using spears and sharp tools — and possibly basic words. **Alias:** Neanderthal man	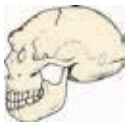
Homo sapiens **Temporal range:** 175 000 years to present. **Located:** ? **Known for:** Possibly being our direct ancestor and producing complex tools, jewellery and paintings on cave walls. **Alias:** Cro-Magnon man and modern human	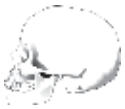

CASE STUDY: Recent findings of missing links in the fossil record

Evidence of interbreeding between Neanderthals and our Homo ancestors?

Ancient DNA is telling us new stories about Neanderthals and also about how closely we may be related to them (reconstructions of Neanderthals are shown in figure 3.94). In 2007, DNA studies suggested that some Neanderthals had red hair and pale skin with similar pigmentation to some modern-day humans. In 2010, another DNA study suggested that most humans have at least 1 to 4 per cent Neanderthal DNA within their genome. This suggests that *Homo sapiens* interbred with Neanderthals. Some studies estimate that Neanderthal DNA is 99.7 per cent identical to modern human DNA, compared to 98.8 per cent similarity between humans and chimpanzees. What will the next fossils discovered, and new technologies dig up?

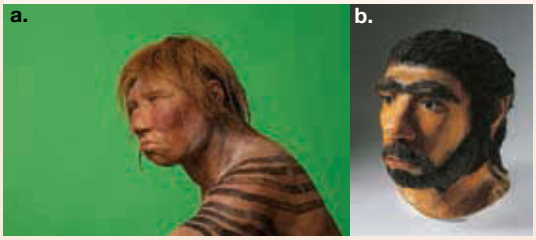

FIGURE 3.94 **a.** Unveiled in 2008, this reconstruction of a Neanderthal female was the first made using ancient DNA evidence. **b.** A modern reconstruction of a Neanderthal

What about the Denisovans?

The first evidence of Denisovans was found in a cave in Siberia known as the Denisovan Cave. All fragments found of this species have been miniscule — mostly teeth and finger bones. Much debate continues on where the Denisovans sit in the evolutionary story, and if they coexisted and interbred with Neanderthals and *Homo sapiens*. Genome comparisons suggest that they interbred with archaic humans and *Homo neanderthalensis*. In fact, evidence of Denisovan DNA is still found in populations today, particularly in individuals in Papua New Guinea and within Aboriginal Australians. The predicted appearance of a Denisovan is shown in figure 3.95.

Who is *Homo antecessor*?

One of the most recent discoveries was *Homo antecessor*. Figure 3.96 shows a reconstruction of the facial features of this species, whose fossil records were found in Spain.

While much debate exists about this species, current thought, supported through amino acid comparisons, places this species as an ancestor of all of *Homo sapiens*, *Homo neanderthalensis* and the Denisovans.

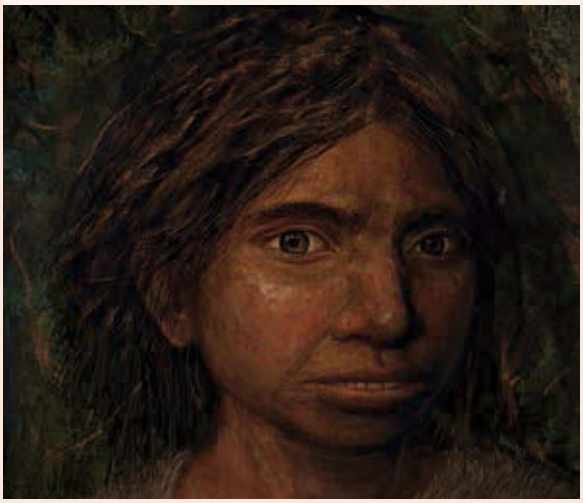

FIGURE 3.95 An artist's impression of a young female Denisovan

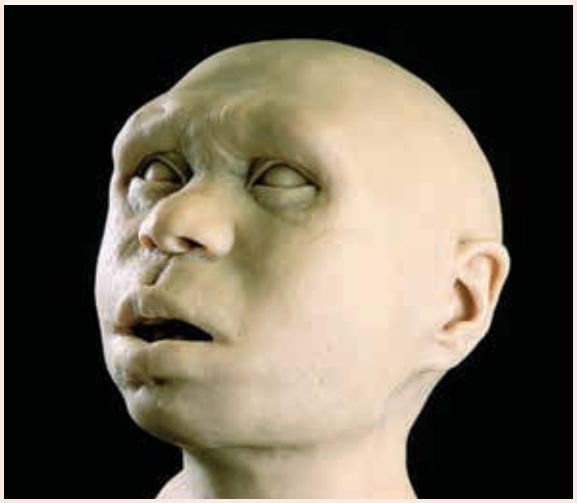

FIGURE 3.96 A reconstruction of *Homo antecessor*

ACTIVTY: Constructing a skull model

a. Select one of the skulls described in this subtopic and research this species.
b. Construct a skull model out of plasticine, dough, clay or another suitable material.
c. Compare the structures in your skull to the structures in the skulls of other members of the class.

on Resources

Weblinks

- Human lineage through time
- Mysterious human ancestor finds its place
- DNA reveals first look at enigmatic human relative
- Ancient girl's parents were two different human species
- What does it mean to be human?

assesson Additional automatically marked question sets

3.11 Exercise

learnON

To answer questions online and to receive **immediate feedback** and **sample responses** for every question, go to your learnON title at www.jacplus.com.au.

Select your pathway

LEVEL 1	LEVEL 2	LEVEL 3
Questions	Questions	Questions
1, 2, 3, 9	4, 6, 8, 10	5, 7, 11, 12

Remember and understand

1. State whether the following statements are true or false. Rewrite any false statements to make them true.
   a. Humans, orang-utans, gorillas and chimpanzees all belong to the same species.
   b. Primates are placental mammals, and many of their features relate to their ancestors having an arboreal (tree dwelling) lifestyle.
   c. Primate hands (and sometimes feet) are able to grasp and manipulate objects using their five digits; they have a prehensile thumb or toe, and nails instead of claws.
   d. Unlike many other groups of mammals, primates only have black and white vision so they are able to detect when particular foods may be ready to eat.
   e. Humans evolved from apes.
   f. A universally accepted theory describes the evolutionary relationships between humans and our erect walking ancestors.
2. State the following classifications for humans.
   a. Class b. Order c. Family d. Genus e. Species
3. List three other members of the Hominidae family.
4. a. Describe features that are common to all primates.
   b. Explain why primates share these features.
5. Describe some of the recent evidence that supports the views Darwin expressed in 1871.

Apply and analyse

6. Did humans evolve from apes? Justify your response.
7. Find out more about the debates regarding interpretation of fossils to develop an evolutionary tree for *Homo sapiens.* What's the problem? Discuss your findings.
8. SIS Research and report on one of the following.
   - Who was Piltdown man? Why was he famous?
   - The discovery of *Homo naledi* and what we know about them.
   - The use of genetic techniques to determine evolutionary relationships between hominins.

Evaluate and create

9.

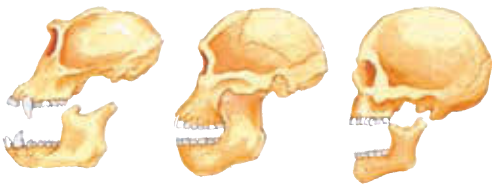

SIS Examine the following illustrated skulls of a chimpanzee, *Australopithecus africanus* and *Homo sapiens*.
   a. Describe how they are similar.
   b. Describe how they are different.
   c. Propose reasons for the differences.

10. SIS Research evidence for (or against) the interbreeding of *Homo sapiens* with *Homo neanderthalensis*. Report your findings and outline your opinion. Justify your response.
11. A very important characteristic that palaeontologists look for in fossils is whether the individual was bipedal (capable of walking on two legs). Investigate features that they look for in a fossil to determine whether this is the case. Create a labelled diagram to show these features.
12. SIS Find out more about Denisovans and the research that is linking them even closer to our species. Compare these findings with previous theories about where they fitted into our family tree.

Fully worked solutions and sample responses are available on your digital formats.

3.12 Exploring extinction

LEARNING INTENTION

At the end of this subtopic you will be able to define extinction, provide examples and causes for it, and describe strategies being used to try to reduce further extinctions caused by human activity.

3.12.1 The link between evolution and extinction

Darwin outlined the importance of extinction in the evolutionary process in *On the Origin of Species*. While he focused less on mass extinctions, he did have many ideas about biological reasons that organisms became extinct, outlining that extinction is a consequence of natural selection.

He focused around the idea that with each new species, the species that have variants with an advantage over other organisms in certain environments will thrive. However, species with less favoured variants will eventually go extinct, as they are unable to compete with other species. Darwin believed that natural selection and extinction are processes that are very closely linked together.

Evolution after mass extinctions

Evidence has found that after every mass extinction, a rapid increase in speciation and the formation of new species occurs. During extinction, organisms that cannot survive in a changing environment die out. This results in a reduction of competition for resources in the environment, meaning some organisms are able to thrive and find a new ecological niche. The opening of new niches and resources for organisms after extinction events often results in adaptive radiation.

3.12.2 See you later, alligator

Scientists estimate that about four species become extinct every hour. Over the next few decades, as many as one million species could be lost forever. How will the loss of biodiversity affect life on Earth?

Extinction

Extinction, or the disappearance of a species and the resulting loss of genetic information from the gene pool, is a natural occurrence. The fossil record shows several times when huge numbers of species became extinct. Species that cannot successfully reproduce under changed environmental conditions will cease to exist. An estimated 99 per cent of all the species that have ever lived are now extinct.

Extinction is much more common in species with low biodiversity and limited variation. When variation exists, changing selective pressures result in some organisms being selected for because they have a favourable variation, allowing for natural selection to occur.

When little variation is present, the chance that a species can survive changing conditions is reduced, leading to their potential extinction.

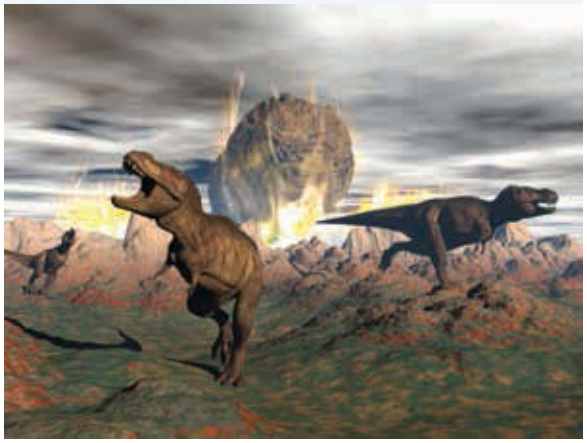

FIGURE 3.97 What caused the extinction of dinosaurs?

Mass extinction

Mass extinction is the term used to describe the dying out of thousands of species all over the world at the same time. Suggested reasons include changes in the climate or meteor strikes. Some examples of mass extinictions include the following.

- The most devastating mass extinction of all occurred about 225 million years ago, in which 96 per cent of all species died out. This included about 90 per cent of the marine life present at the time.
- Around 65 million years ago, more than 75 per cent of all species died out. This included more than half the marine species, many terrestrial plants and animals such as the dinosaurs.
- About 10 000 years ago, another mass extinction occurred, this time involving many species of giant mammals. During this extinction, many large marsupials in Australia and placental species in other countries became extinct.

TABLE 3.3 How do you think these mass extinctions affected the species that survived? (mya = millions years ago)

Main event	Epoch	Mass extinction
Modern humankind	Quaternary 2 mya – present	Human activities threaten mass extinction in modern times
Early flowering plants; origin of birds	Cretaceous 146 – 65 mya	76% of species lost 47% of genera lost
Spread of dinosaurs, ammonites and cycads	Triassic 245 – 208 mya	Extinction of many marine species
Primitive reptiles and paramammals; appearance of beetles and conifers	Permian 286 – 245 mya	96% of species lost 84% of genera lost
Rise of mosses and ferns, ammonites and spiders	Devonian 410 – 360 mya	82% of species lost 55% of genera lost
Appearance of primitive fishes, trilobites, molluscs and crustacea	Ordovician 505 – 440 mya	85% of species lost 60% of genera lost

3.12.3 Why are species disappearing?

Over the last 100 years, the number of extinctions has dramatically increased. Some of the reasons are outlined in this section.

Deforestation

Rainforests provide a home for a large number of the world's species. Over 60 000 species of spiders and insects live in the Amazonian rainforest. **Deforestation** over the past 50 years has removed half of the world's forests. This has been undertaken to provide land for farming, woodchips, timber, fuel and sites for urban development as well as mines and dams. In the past 200 years, Australia has cleared two-thirds of its rainforests.

DISCUSSION

Discuss the pros and cons of a situation in which developers want to remove trees in a forest to provide land for housing. They plan to provide the home-buyers with free seeds to re-vegetate the area. Conservationists disapprove of the plan.

Introduced species

Introduced species, such as rabbits and cane toads, may be better able to hunt for food and living space than native species. In this event, the population of introduced species increases while the number of native species decreases.

deforestation the process of clearing trees to convert the land for other uses

introduced species a species not native to an ecosystem brought in from another ecosystem

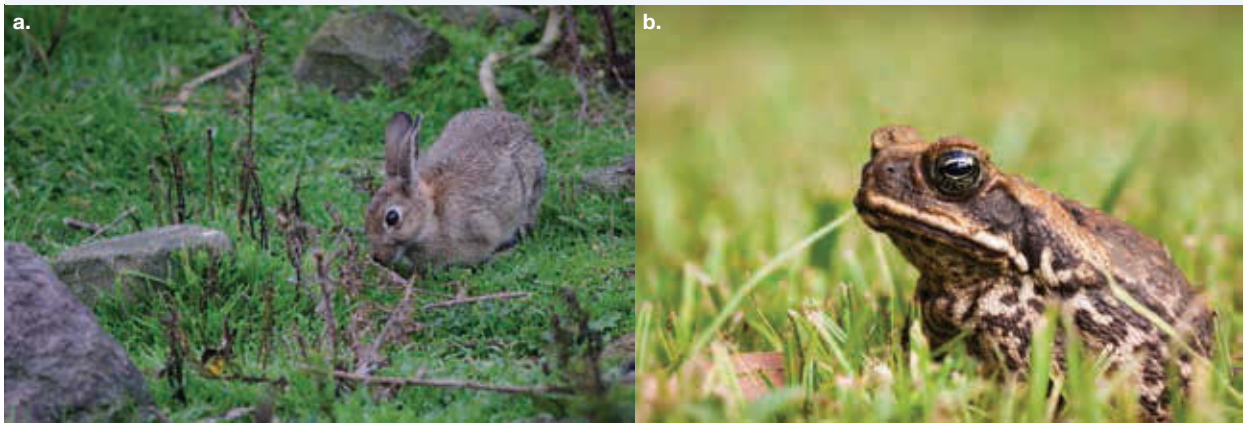

FIGURE 3.98 **a.** Rabbits and **b.** cane toads both were species introduced to Australia that greatly affected native species.

Hunting

Some species are hunted by people for meat, hide, horns, feathers or eggs, or because they are seen as a threat to domesticated species.

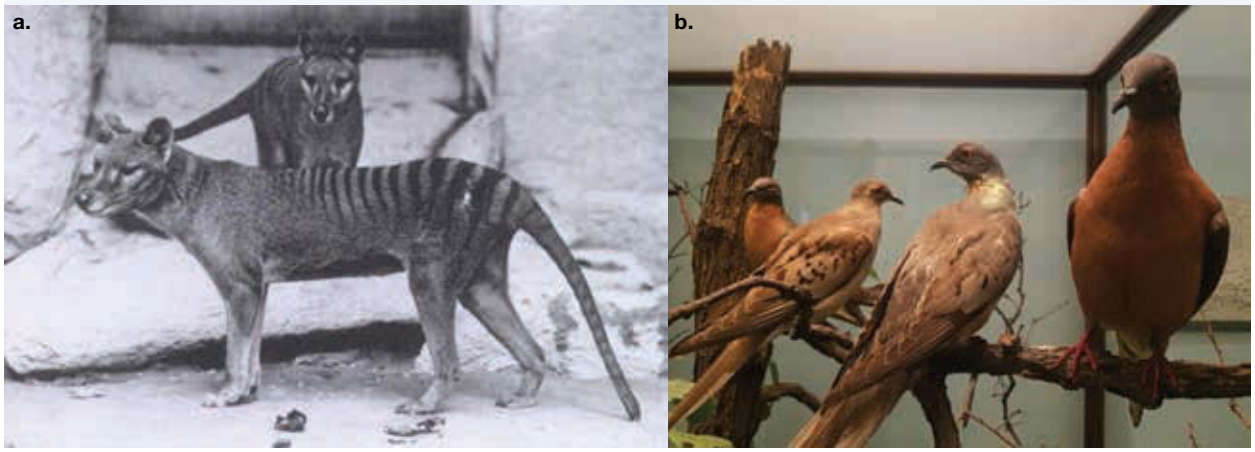

FIGURE 3.99 **a.** Thylacines were hunted to extinction because bounties were placed on them due to fear of them killing farm animals. **b.** Passenger pigeons, once one of the most prevalent birds worldwide (numbering in the billions), were hunted for food, leading to their extinction.

DISCUSSION

As a class or in groups, brainstorm other outcomes or effects on humans if genetic biodiversity is reduced.

on Resources

Video eLesson Deforestation (eles-2709)

SCIENCE AS A HUMAN ENDEAVOUR: Preventing extinction

Humans have at last realised the importance of genetic biodiversity on our planet. The following approaches in Australia and overseas are attempting to save some of our endangered species from extinction.

- National parks are being established so that species numbers can be monitored. For example, the number of Chinese giant pandas is increasing as more reserves are set up where they can breed, free from human interference.
- Botanical gardens and zoos are being maintained so that plants and animals can be bred in captivity.
- Existing areas are being protected by fencing them off. For example, sand dunes at beaches are sometimes closed off to allow the growth of plants and the reintroduction of animal species.

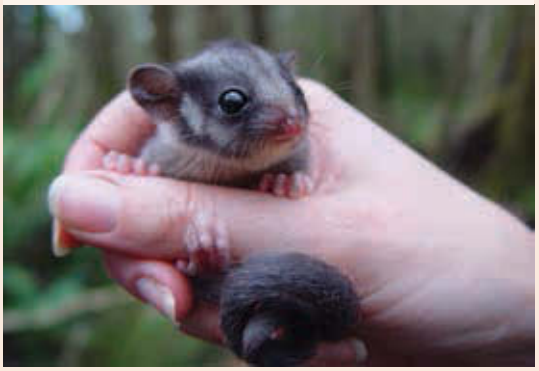

FIGURE 3.100 The Leadbeater's possum is an endangered animal.

Conservation of species in Victoria

Researchers at Melbourne Zoo and Healesville Sanctuary are actively involved in the breeding in captivity of endangered species. This program enables species to be returned to the wild, and some members of the species to be preserved in case wild populations die out. The long-footed potoroo, Leadbeater's possum (seen in figure 3.100), helmeted honeyeater and orange-bellied parrot have all been saved from extinction in this manner, and large breeding populations are now established in the wild.

DISCUSSION

Which one of the three approaches to preserve genetic diversity do you prefer? Why?

3.12.4 Case studies of extinction

Over time, many organisms have become extinct — whether due to changed environments or the actions of humans.

CASE STUDY: Dead as a dodo

What is a dodo?

The dodo was a bird with a large, hooked beak and a plume of white feathers on its rear. It was first sighted by Europeans on Mauritius, an island in the Indian Ocean, in 1598. In 1681, only 83 years later, all dodos were extinct!

Survival and environmental changes

Although the dodo could not fly, it was believed to have evolved from an ancestor (similar to a pigeon) that could fly. At the time that this ancestor landed on Mauritius, over four million years ago, its new habitat had a plentiful food supply and contained no predators. Scientists believe that with no natural predators the dodo did not need to fly and so evolved into a flightless bird.

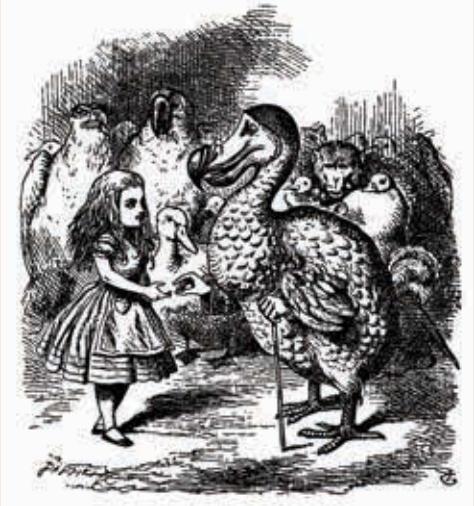

FIGURE 3.101 Dodos are now alive only in storybooks such as *Alice in Wonderland*

Goodbye dodo

The dodo's nests were on the ground since it was flightless. This and a lack of natural predators made the dodo easy prey for the Dutch sailors who discovered them, and subsequent Portuguese invaders would club the birds to death for sport or food. However, one of the main causes of extinction was the destruction of the forest in which dodos lived. This led to a reduced food supply. The other major cause was the introduction by humans of new species, such as cats, rats and pigs, which destroyed their nests.

CASE STUDY: Losing more than your stripes

What is a quagga?

Quaggas formerly lived in South Africa. They were a variety of zebra with a distinctive patch of stripes around the head, neck and front portion of their body. The unusual stripes, like those on zebras, may have rendered the animal less visible and given some protection against predators and parasites (such as blood-sucking flies). Can you suggest a reason for the variation of stripes in the quagga compared to other types of zebra?

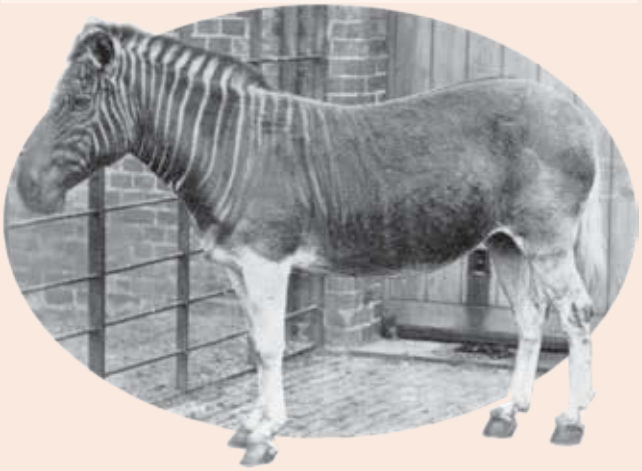

FIGURE 3.102 Will quaggas make a reappearance?

Goodbye quaggas?

Like other grazing mammals, quaggas were hunted by settlers who saw them as competitors for the grazing of their sheep, goats and other livestock. It has been recorded that their flesh was eaten and their skin was used as grain bags and leather. Quaggas became extinct when a quagga mare at Amsterdam Zoo died on 12 August 1883. This realisation did not register until many years later.

A chance return?

A project in South Africa involves an attempt to bring back the quagga from extinction and reintroduce it into reserves in its former habitat. This project is possible because DNA analysis has shown that the quagga was actually a subspecies of a type of zebra that is still alive. It is hoped that some quagga genes still exist in the populations of these zebras. By selectively breeding zebra individuals to concentrate the quagga genes, they may be able to bring back some of the features (for example, colouration) of the extinct quagga.

CASE STUDY: Researching the comeback of thylacines

The Tasmanian tiger or thylacine (*Thylacinus cynocephalus*) looked like a large, long dog with stripes, a heavy stiff tail and a large head. An adult thylacine was about 58 centimetres tall, about 180 centimetres long (including the length of its tail) and could weigh up to 30 kilograms. It was carnivorous, had large powerful jaws, and fed on kangaroos and rodents. Although it looked like a dog, it was a marsupial with a pouch and was more closely related to kangaroos and koalas.

Goodbye thylacines

The introduction of sheep as livestock in 1824 in Tasmania resulted in conflict between the settlers and the thylacines. In 1830, thylacine bounties were introduced by the Van Diemens Land Company and, by 1888, the Tasmanian parliament had placed a price of one pound per thylacine's head. It was not until 1909, after 2184 bounties were paid, that the government bounty scheme was terminated.

By 1910 thylacines were rare, and in 1933 the last thylacine to be captured was sold to Hobart Zoo. This thylacine died on 7 September 1936 and it was in this year that thylacines were added to the list of protected wildlife. In 1986, thylacines were declared extinct by international standards.

A possible comeback for thylacines?

For many years, all that was left of thylacines were specimens in museums around the world. Although most were skin and bones, a few were joeys preserved in alcohol or formaldehyde. The Melbourne Museum was fortunate to have one of these joeys, which was very well preserved.

Developments in technology over the last decade are prompting talk of the possibility of 'de-extinction'. University of New South Wales' paleontologist and de-extinction expert Mike Archer explored the idea of cloning thylacines in the early 2000s. While he has not yet achieved success with thylacines, in 2013 he was successful in the cloning of embyros of the extinct gastric brooding frog.

In 2017, a University of Melbourne team led by Andrew Pask sequenced the genome of Melbourne Museum's thylacine joey. The next challenge will be to make an entire functioning genome. Although the technologies have not yet been developed to the point that this is currently possible, some of the latest tools, such as CRISPR (refer to subtopic 2.12.5), bring the possibility one step towards a future reality.

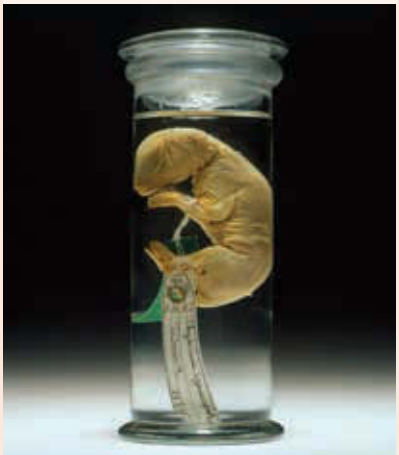

FIGURE 3.103 A preserved thylacine fetus. What are the implications of cloning extinct animals?

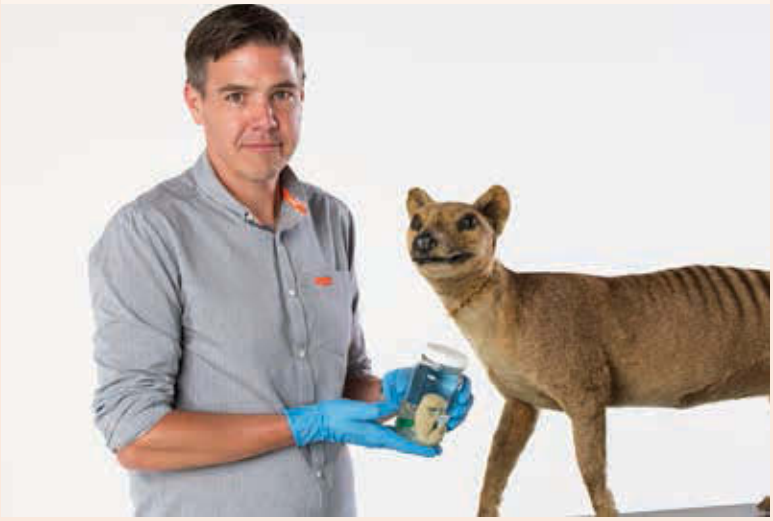

FIGURE 3.104 Andrew Pask, pouch joey specimen, and taxidermic thylacine

on Resources

Video eLesson Zoos Victoria case study: the eastern barred bandicoot (eles-2468)

Weblink How we'll resurrect the gastric brooding frog and the Tasmanian tiger

assess on Additional automatically marked question sets

3.12 Exercise

learnON

To answer questions online and to receive **immediate feedback** and **sample responses** for every question, go to your learnON title at www.jacplus.com.au.

Select your pathway

LEVEL 1	LEVEL 2	LEVEL 3
Questions	Questions	Questions
1, 2, 6, 8	3, 4, 7, 10, 12	5, 9, 11, 13, 14

Remember and understand

1. State whether the following statements are true or false. Rewrite any false statements to make them true.
   a. Species that cannot successfully reproduce under changed environmental conditions will cease to exist.
   b. About 65 million years ago, more than 75 per cent of all species died out.
   c. The most devastating mass extinction of all occurred about 225 million years ago, in which 96 per cent of all species died out.
   d. Removal of one species has no effect on the rest of the organisms in that food web.
   e. The smaller the genetic diversity within a species, the better its chances of surviving in changing environmental conditions.
   f. Botanical gardens and zoos are being maintained so that plants and animals can be bred in captivity.
   g. National parks are being established so that species numbers can be monitored.
   h. The dying out of thousands of species all over the world at the same time is referred to as a mass extinction.
2. Identify three major factors leading to the extinction of species.
3. Describe three ways in which humans are attempting to preserve endangered species.
4. Explain why it is important to humans that genetic biodiversity be as large as possible.
5. Explain why breeding in captivity is encouraged.
6. What is a mass extinction? Give three examples of mass extinctions.

Apply and analyse

7. a. What is a dodo and how is it thought to have become extinct?
   b. Why did the dodo build its nests on the ground and lose its ability to fly?
   c. Suggest strategies to protect the dodo if it were alive today.
8. a. Summarise ways in which humans are attempting to bring back extinct animals.
   b. Do you believe that extinct animals should be brought back? Justify your response.
9. Outline the links between extinction and natural selection as described by Darwin. Provide a clear example of this.
10. Investigate the rate of extinction of Australian animals or plants since European settlement and suggest causes and implications of this.

Evaluate and create

11. Choose one of the following extinct organisms to research. Describe the animal and its lifestyle, and evaluate theories around of the cause of its extinction.
    - Elephant bird (*Aepyornis maximus*)
    - Flightless ibis (*Xenicibis xympithecus*)
    - Giant lemur (*Archaeoindris fontoynontii*)
    - Giant moa (*Dinornis novaezealandiae*)
    - Aurochs (*Bos primigenius*)
    - An extinct animal of your choice
12. a. Find out more about one of the animals listed that scientists are considering bringing back from extinction.
    - Dodo
    - Gastric-brooding frog
    - Pyrenean ibex
    - Moa
    - Woolly mammoth
    - Tasmanian tiger
    - Irish elk
    - Quagga
    - Steller's sea cow

    b. Decide whether you think your selected extinct animal should be 'brought back' to live in the modern world. Justify your decision.
13. SIS Evaluate theories about the causes of the extinction of the dodo, the quagga and the thylacine.

14.

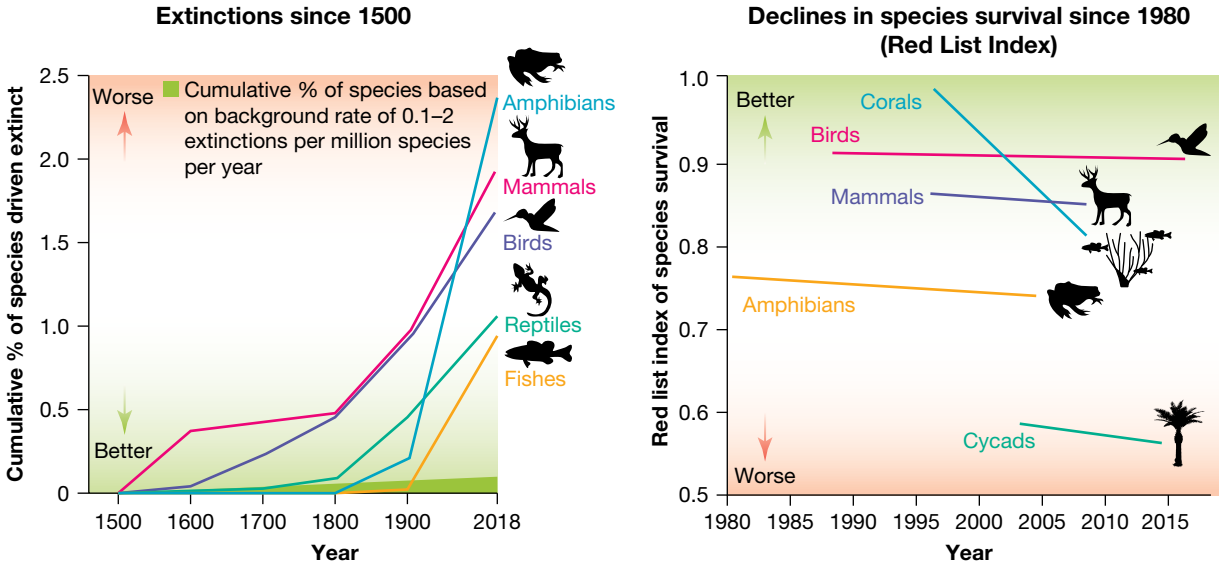

SIS Analyse the following two graphs.

a. Explain what has happened to the extinction of species over time.
b. Why might a greater percentage of amphibians be extinct compared to other organisms?
c. Propose events that may have lead to the massive spike in extinctions.
d. The Red List Index represents the biodiversity of species. As the index drops, the biodiversity is decreasing. What does a higher Red List Index suggest about the chance of extinction?
e. Describe what is happening with corals and cycads worldwide. What does this suggest for these species?
f. The line of birds and mammals has stayed relatively constant. Propose what this might mean.

Fully worked solutions and sample responses are available on your digital formats.

3.13 Tapestries within our biosphere

LEARNING INTENTION

At the end of this subtopic you will be able to describe how life from the past, present and future is connected.

Throughout history, life on Earth has been continually changing. The evolution of species has been linked not only to their environments but also to each other. Like threads in a three-dimensional tapestry, the components that make up our Earth's biosphere are interwoven on many different levels.

3.13.1 Prokaryotes change our planet

When the first signs of life appeared on Earth, its atmosphere was not as it is today. There was no oxygen for cellular respiration and no ozone layer to protect organisms from the sun's harmful ultraviolet radiation.

The first cellular organisms to appear were prokaryotes, such as bacteria. Fossils of prokaryotes have been found in 3.5-billion-year-old rocks (such as in stromatolites, as discussed in section 3.8.1), and fossil records suggest that mounds of these bacteria once covered the Earth.

Mutations, biodiversity, and oxygen

Various types of mutations occurred in these prokaryotes. This resulted in an increasingly diverse range of new life forms. The selection of a sequence of these mutations enabled some bacteria to harvest energy from the sun and use carbon dioxide in the atmosphere to make their own food. Using this process of photosynthesis, they released oxygen back into the atmosphere. Over time, this changed the composition of Earth's atmosphere, with some of the oxygen also being converted into ozone, which later formed the ozone layer.

3.13.2 Eukaryotic cells finally appear

Eukaryotic cells finally made their entrance on Earth around 1.8 billion years ago. These cells differed from **prokaryotic cells** in that they contained a variety of membrane-bound organelles. These included a nucleus, endoplasmic reticulum and Golgi bodies. Some scientists have suggested that these may have originated from deep folding of the plasma membrane.

The fossil record suggests that organisms made up of many eukaryotic cells appeared about one billion years ago. Cells within these multicellular organisms became specialised for particular functions.

3.13.3 Endosymbiotic theory of evolution

One of these organisms living within another in a mutually beneficial relationship is called **endosymbiosis**. As outlined in 2.13.4, the **endosymbiotic theory** (also shown in figure 3.105) proposes that some of the organelles in modern-day eukaryotes were once prokaryotic microbes. This theory suggests that the host cell and some of its ingested bacteria evolved together to become so dependent on each other that — over time — they could not live without each other.

Chloroplasts and mitochondria contain their own DNA

Chloroplasts and **mitochondria** are membrane-bound organelles that are found in eukaryotic cells. They possess striking similarities to prokaryotic cells. They are surrounded by a double membrane and contain their own DNA, which is different and separate from the DNA located within the nucleus. Their DNA is used to produce many of the proteins (such as enzymes) that are essential for their function. These organelles also reproduce like bacteria and coordinate their own DNA replication and division.

It is thought that animals and plants shared a common ancestor that had acquired mitochondria by the process of endosymbiosis. Later, plants also acquired chloroplasts, and their evolutionary path diverged from that of animals.

With increased numbers of photosynthetic organisms, the amount of oxygen in the atmosphere also increased. This provided an environment with new selective pressures and conditions suitable for the evolution of a variety of organisms that could use this oxygen in the process of cellular respiration. This process removed oxygen from the atmosphere and released carbon dioxide back into it.

eukaryotic cells cells that possess membrane-bound organelles such as a nucleus and mitochondria; e.g. animals, plants, fungi and protoctistans

prokaryotic cells cells that do not have a nucleus or other membrane-bound organelles; e.g. bacteria

endosymbiosis a process that describes the evolutionary origin of mitochondria and chloroplasts within eukaryotic cells

endosymbiotic theory a theory that can be used to describe the evolutionary origin of mitochondria and chloroplasts in eukaryotic cells

chloroplasts membrane-bound organelles which are the site of photosynthesis

mitochondria membrane-bound organelles where cellular respiration occurs

ACTIVITY: Constructing models

Construct models to link the endosymbiotic evolution theory to either mitochondria or chloroplasts.

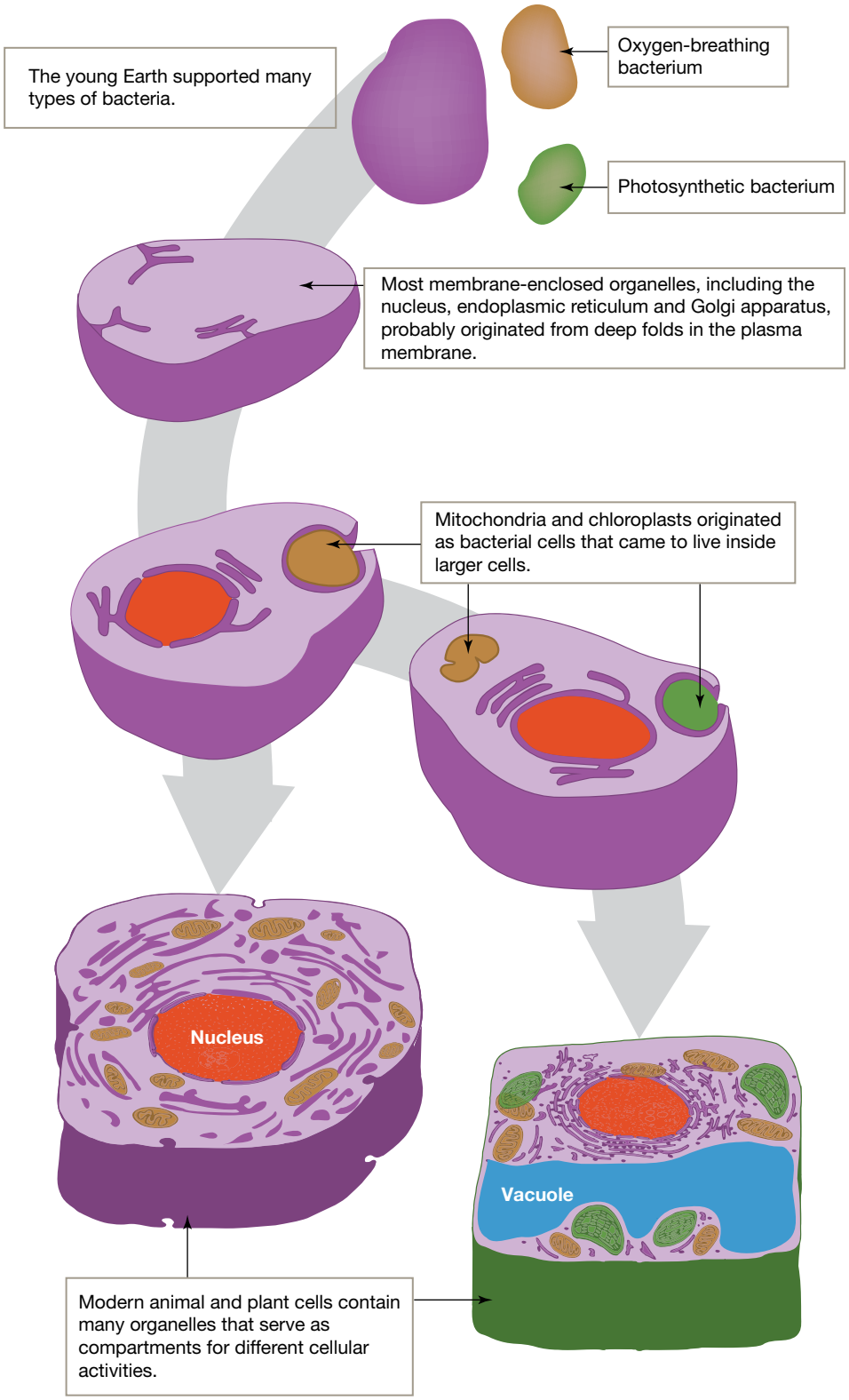

FIGURE 3.105 The endosymbiotic theory

EXTENSION: Symbiotic superpowers

In various science fiction and superhero stories, numerous characters (usually the nemesis or enemy of a superhero) can steal superpowers from others. Did you know that some organisms can actually do this?

Amid the diversity of life currently on our planet, some animals have evolved mechanisms to be able to incorporate organelles (such as chloroplasts) or specialised cells from other species into their own bodies and then use the functions of what they have stolen.

Stealing stinging powers

Phidiana crassicornis, a type of nudibranch, can extract the stinging organelles (cnidocytes) from jellyfish and coral and insert them into their own tissue, giving them a weapon that they didn't have before! Once they use these cells, however, they need to find a fresh supply. This is not the case with *Elysia chlorotica*.

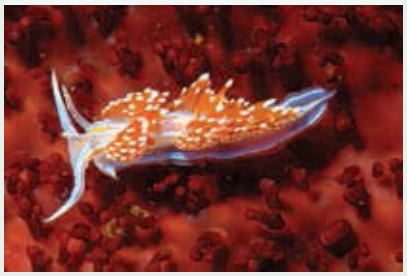

FIGURE 3.106 The nudibranch *Phidiana crassicornis* can extract stinging cells from jellyfish and coral to use as a weapon.

Solar-powered animals

One recent discovery is a type of sea slug, *Elysia chlorotica*. These sea slugs steal chloroplasts from algae and then start photosynthesising themselves. Some scientists view this as a type of symbiosis at a genetic level, with partners sharing genes.

After just one single meal of algae (*Vaucheria litorea*), *Elysia chlorotica* possesses the ability to photosynthesise for life. This phenomenon is sometimes referred to as **kleptoplasty** and the captured plastids as **kleptoplasts** (the suffix *klepto* means to steal).

Because these chloroplasts are in the somatic cells and not the gametes of the sea slugs, they are not inherited when the slugs reproduce. Their offspring need to have their own meal of algae to gain the ability to photosynthesise.

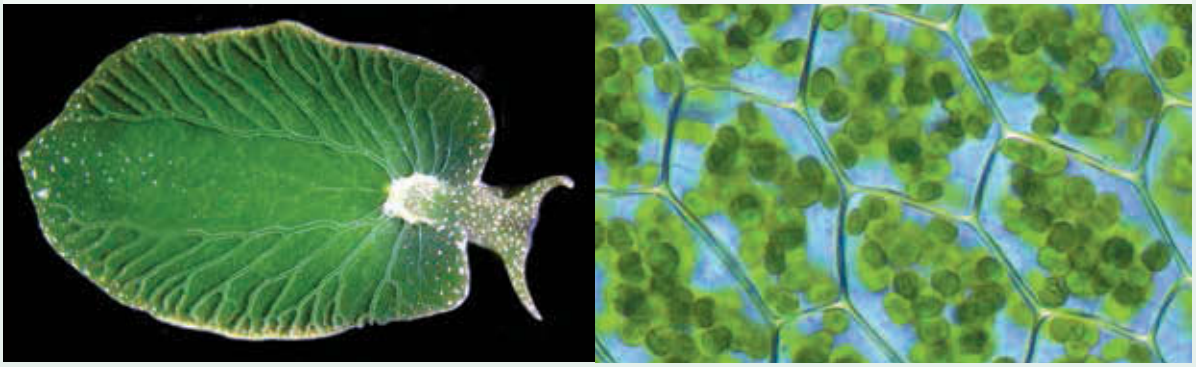

FIGURE 3.107 Sea slugs of the species *Elysia chlorotica* steal chloroplasts from algae and gain the ability to photosynthesise.

We can't survive without you!

Scientists have also discovered that not only is the association between *Elysia chlorotica* and *Vaucheria litorea* specific, it is also obligate. This means that the algae are essential to the life cycle of the sea slug. *Elysia chlorotica* will not complete metamorphosis and develop into an adult in the absence of its algal prey.

ACTIVITY: Investigating 'stolen' functions

Find out more about organisms that 'steal' functions from other species. Create either a summary poster or a story that shows what you have found.

kleptoplasty a process in which one organism captures the plastids from another organism and integrates them into its cellular structure

kleptoplasts captured plastids

on Resources

Weblink	Attenborough on *Materpiscis attenbouroughi*
assesson	Additional automatically marked question sets

3.13 Exercise

learnon

To answer questions online and to receive **immediate feedback** and **sample responses** for every question, go to your learnON title at www.jacplus.com.au.

Select your pathway

LEVEL 1	LEVEL 2	LEVEL 3
Questions	Questions	Questions
1, 4, 5, 9	2, 6, 7, 11	3, 8, 10, 12

Remember and understand

1. State whether the following statemens are true or false. Rewrite any false statements to make them true.
   a. The evolution of species has been linked not only to their environments but also to each other.
   b. When the first signs of life appeared on Earth, there was no oxygen in the atmosphere for cellular respiration and no ozone layer to protect organisms from the sun's harmful ultraviolet radiation.
   c. Some of the oxygen produced by photosynthesis was converted into ozone, which later formed the ozone layer.
   d. Eukaryotic cells appeared on Earth before prokaryotic cells.
   e. Increased numbers of photosynthetic organisms led to increased levels of oxygen in the atmosphere.
   f. After just one single meal of algae (*Vacheria litorea*), a type of sea slug *Elysia chlorotica* possesses the ability to photosynthesise for life.
2. a. Approximately how long ago did cellular organisms appear on Earth?
   b. State the first type of cellular organisms to appear on Earth.
   c. Approximately how long ago did eukaryotic cells first appear on Earth?
3. State the types of scientific approaches that scientists may need to use to solve the mysteries of the evolutionary relationship between *Elysia chlorotica* and *Vaucheria litorea*.
4. Identify a way in which prokaryotic and eukaryotic cells differ from each other.
5. Describe features that mitochondria and chloroplasts have in common.
6. Explain how *Elysia chlorotica* adults can contain chloroplasts when their sex cells (eggs) do not.

Apply and analyse

7. The relationship between *Elysia chlorotica* and *Vaucheria litorea* is specific and obligate.
   a. What does this mean?
   b. Research and describe another example of a obligate relationship.
8. Find out more about the evolution of one of the following options and write a report on your findings.
   a. Chloroplasts and mitochondria
   b. *Elysia chlorotica* and *Vaucheria litorea*
   c. Prokaryotic cells and eukaryotic cells
9. SIS Research and report on scientific contributions or research from one of the following eminent Australian palaeontologists: Michael Archer, Malcolm Walter, Neil Archbold, Neil Marshall, Alan Partridge, David Haig, John Laurie, Dana Milder or John Mortimer.

Evaluate and create

10.

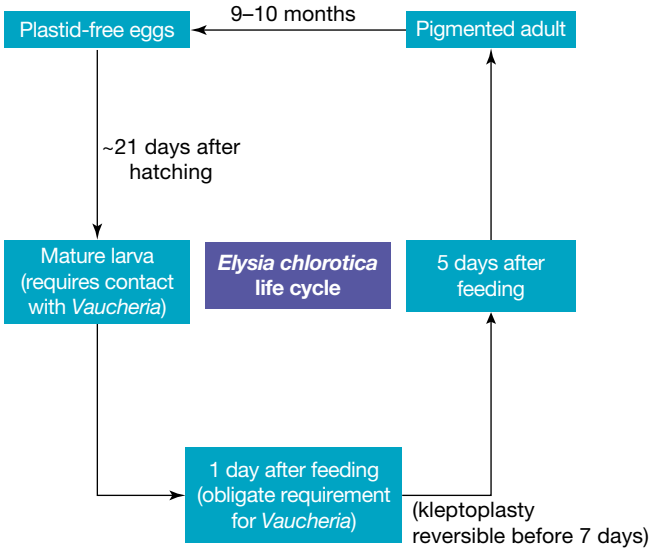

Examine the following figure.
    a. At what age do these sea slugs reproduce?
    b. Do the eggs of *Elysia chlorotica* contain chloroplasts?
    c. Describe what happens five days after the larva feed on algae.
    d. Outline an evolutionary advantage of the relationship being selected for.
    e. Explain a future application of this knowledge.
    f. Propose a hypothesis about this process that could be investigated.

11. A 268-million-year-old fossil found on the southern coast of NSW by Professor Guang Shi of Deakin University is considered to contain two species of fossilised bacteria that lived in symbiosis with a burrowing animal. Shi suspects that the animal acted like a gardener, cultivating the bacterial species best suited to changing climatic conditions.
    a. Research and report on Shi's research.
    b. Research and report on other research related to palaeobiology, palaeogeology and global change.
    c. Imagine you are a palaeobiologist or palaeogeologist. Suggest three research questions you may be involved in investigating.
12.

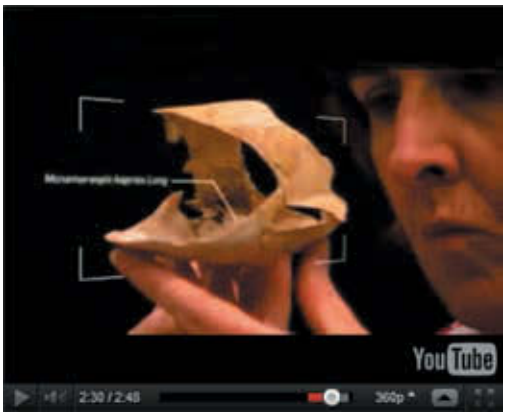

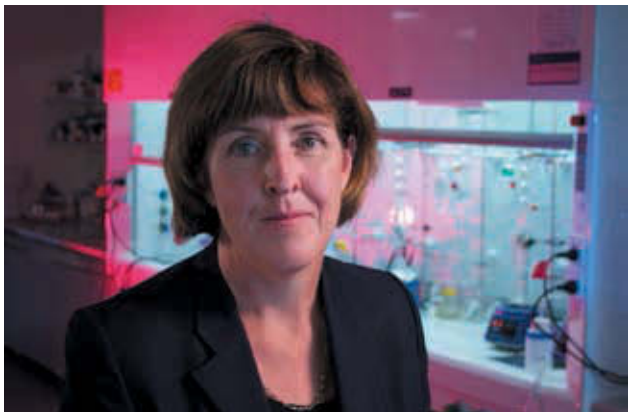

SIS In 2008, palaeontologist Kate Trinajstic from Curtin University in Perth made one of Australia's most significant fossil discoveries. The famous 'mother fish' fossil, *Materpiscis attenboroughi* (named after the well-known science presenter David Attenborough) pushed back the earliest known live birth an astonishing 200 million years. The analysis of her discovery brought together scientists from different science disciplines and showed the need to develop new techniques for further investigations.

    a. Find out more about Dr Trinajstic's 'mother fish' fossil. Clearly describe this fossil and evaluate the ways in which it changed our evolutionary theories.
    b. Dr Trinajstic is now working with Kliti Grice (Professor of Chemistry at Curtin University and Director of the Western Australia Organic and Isotope Geochemistry Centre) to identify biomarkers in fossils that will reveal what the fish were made of and what they ate. Research and report on the following.
        i. The use of biomarkers to find out more about fossils
        ii. Organic and isotope geochemistry

Fully worked solutions and sample responses are available on your digital formats.

3.14 Thinking tools — Gantt charts

3.14.1 Tell me

What is a Gantt chart?

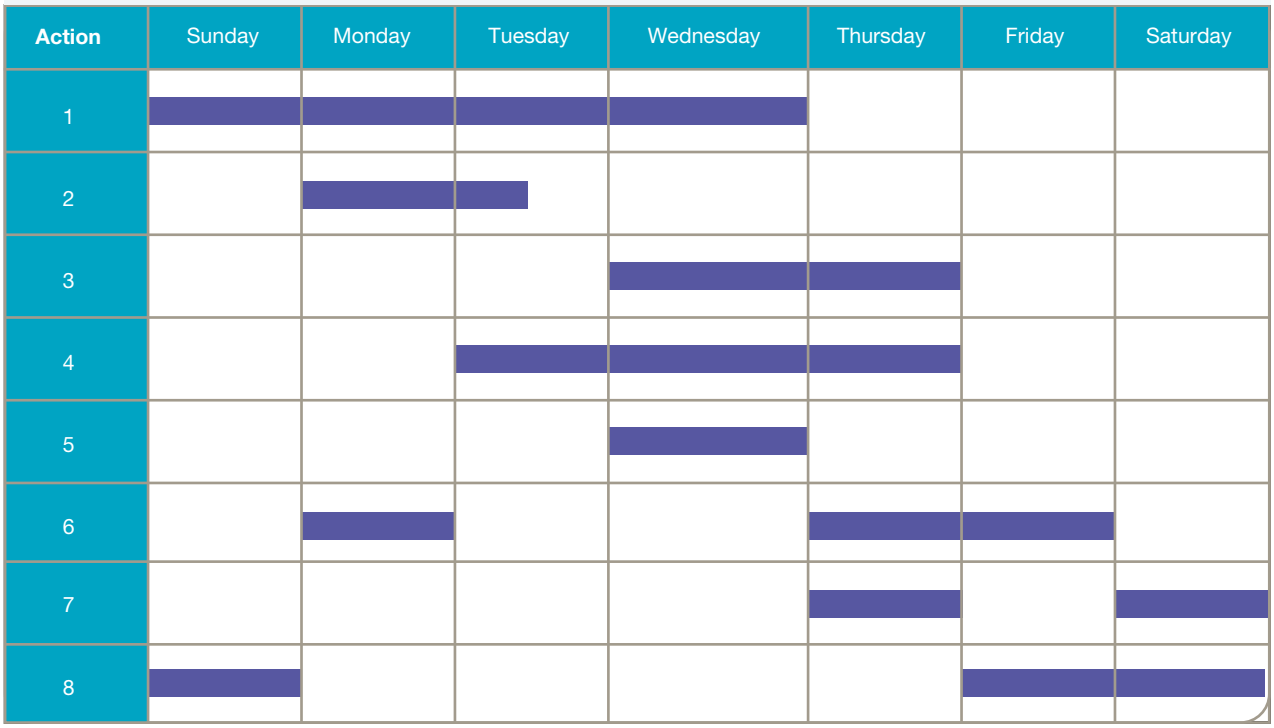

FIGURE 3.108 A Gantt chart used as a schedule

Gantt charts (also known as harmonograms) are a type of bar chart split into different columns to show sequences of events. They have a variety of purposes, and can be used not only in science, but also for general purposes such as for scheduling, as seen in figure 3.108.

Why use a Gantt chart?

Gantt charts provide an easy way to visualise not only the order of events, but also the length of time of those events. They are quick to read and analyse.

In many situations, they are preferable to other visual thinking tools such as storyboards, because they do not rely on additional factors such as diagrams or sketches.

3.14.2 Show me

In order to create a Gantt chart you should:

1. Write a list of events or scenarios involved in your topic.
2. Note down the timelines for each of these; for example, this may be in millions of years (as is the case with evolution), years or days of the week.
3. Create an appropriate time scale for your chart and place this at the top of your chart, running vertical lines to separate periods.
4. Add your different events, individuals or scenarios down the left of the time scale.
5. Add bars in each row to show the timeframes for each event, individual or scenario.

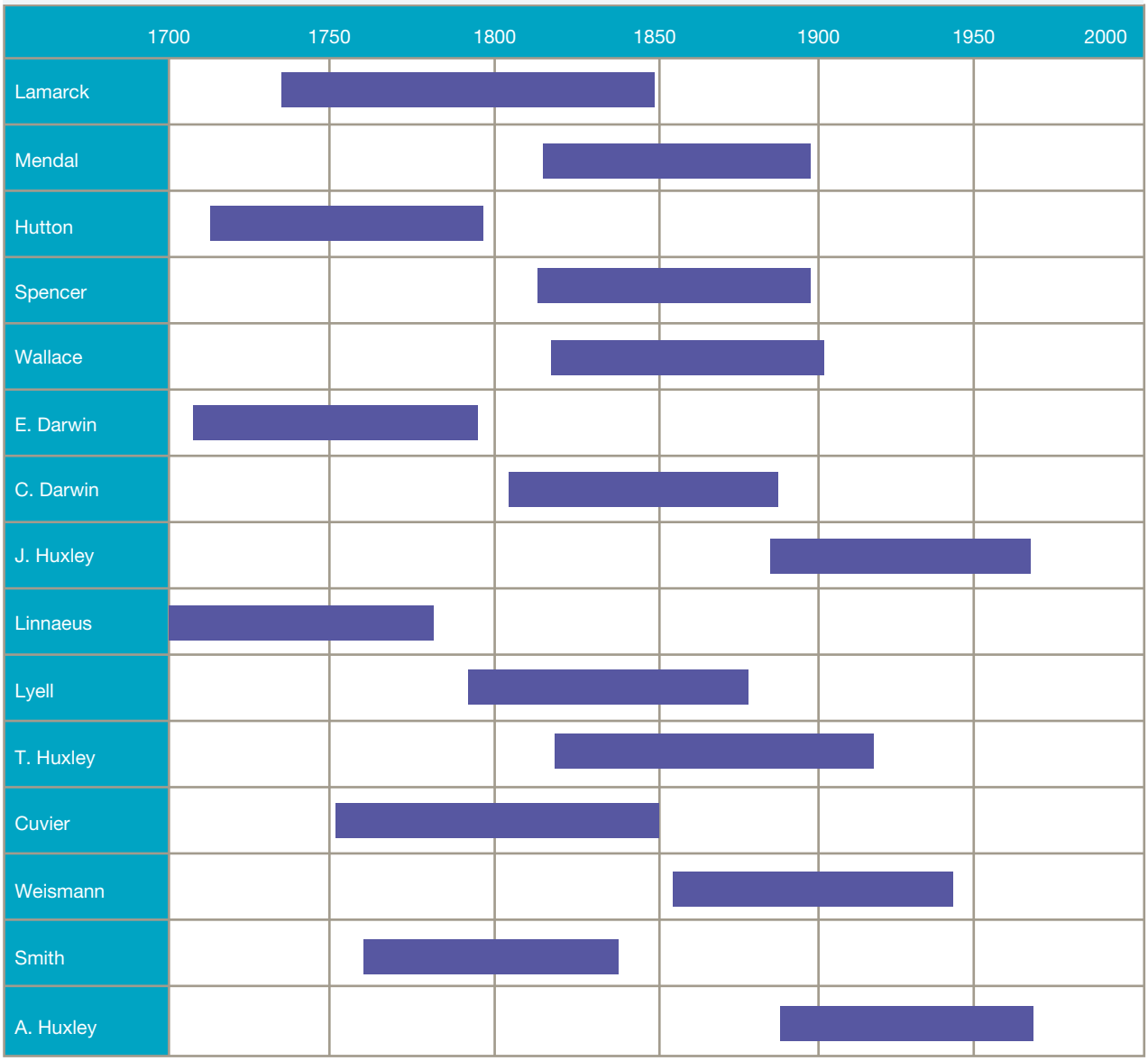

FIGURE 3.109 A Gantt chart showing the lifetimes of some of the main individuals involved in adapting the different theories of evolution

An example is shown in figure 3.109, showing some of the main individuals involved in adapting the different theories of evolution.

3.14.3 Let me do it

3.14 ACTIVITIES

1. Using figure 3.51 from subtopic 3.7, create a Gantt chart, sharing the fossil record of life as it has existed on Earth.
2. Research current theories on human evolution and the appearance of different hominin species over time. Use a Gantt chart to summarise some of your findings.
3. Find out more about an aspect of human evolution that interests you and construct a Gantt chart to share what you have found out.
4. a. Find out more about the 'hobbit-like' human ancestor (*Homo floresiensis*) and the various scientific discussions about its lineage.
   b. Use a Gantt chart to summarise your findings.

Fully worked solutions and sample responses are available in your digital formats.

3.15 Project — Natural selection board game

3.15.1 Scenario

Most people in Australia today have played a board game such as *Monopoly, Scrabble* or *Snakes and Ladders* sometime in their life. Australia's love for an old-fashioned board or card game is still going strong — evident during the 2020 pandemic when, alongside toilet paper, board and card games were sold out in record speed! Apart from being a great choice when there's no electricity and that they can be played and enjoyed by people from different generations, psychologists suggest that their continued popularity can also be attributed to the winner being determined as much by luck as by skill. In this way, board games are much like real life!

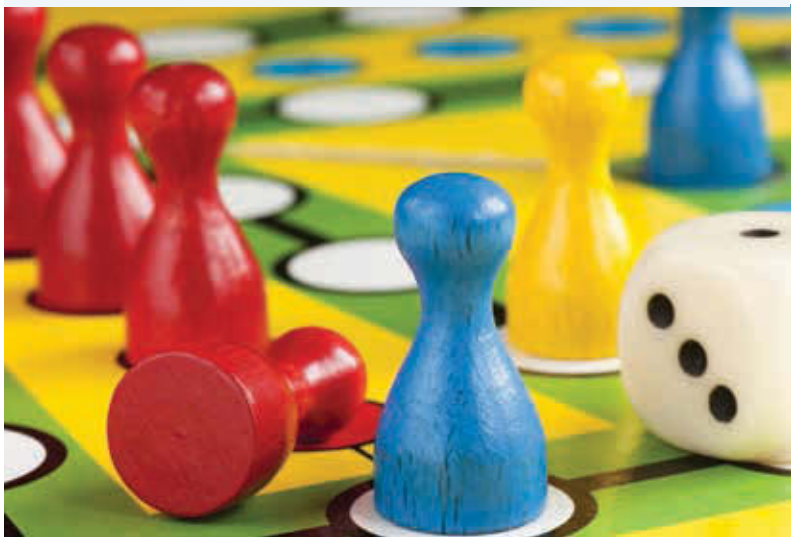

FIGURE 3.110 The popularity of board games is still going strong.

The effectiveness of using game play as a way of teaching concepts is the stock-in-trade of the educational game company BrainGames, which produces computer games that teach science, maths, history and geography concepts. Games such as *The Revenge of Pavlov's Dogs* and *Where in the World is Amerigo Vespucci?* have made them the leader in the educational games market. However, keen to exploit the non-computer-equipped market sector, BrainGames now want to branch out into board games, and the first board game they want to produce is to be based on one of the key ideas of biology.

3.15.2 Your task

As part of the Games Development Division at BrainGames, you and your team are to develop a prototype board game based on the idea of natural selection and evolution. In this game, players will be able to select a variety of characteristics to give an organism and then, over the course of the game, see whether these organisms survive intact as their environment is changed. Your prototype must include:

- a game board
- game pieces
- a rule book.

You may also choose to include game mechanics such as cards, spinners or dice.

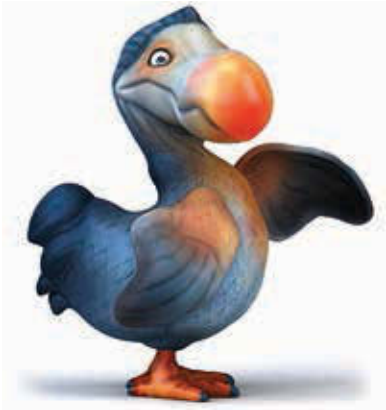

FIGURE 3.111 Will the organism you create be more successful than the dodo?

on Resources

ProjectsPLUS Natural selection — the board game! (pro-0112)

3.16 Review

Access your topic review eWorkbooks

Topic review Level 1	Topic review Level 2	Topic review Level 3
ewbk-6597	ewbk-6599	ewbk-6601

on Resources

3.16.1 Summary

Classification

- The main way we name species is through the binomial system of nomenclature, which involves giving species a two-word name. The first word is the genus and the second is a descriptive term; for example, *Homo sapiens*.
- Although genetic technologies have blurred the lines of our classification system, our usual definition of species refers to individuals within a group that can interbreed to produce fertile offspring.

Biodiversity

- Biodiversity (or biological diversity) relates to variation within living things. It can be described in terms of an ecosystem, at the level of species, or even at the level of individual genes.
- Genetic diversity refers to differences between individuals (due to differences in genes and DNA), while species diversity refers to the number of different species that inhabit a particular community.
- Mutation can occur in all organisms and is the source of new genetic variation.
- Mutations are important to asexually reproducing organisms because this is the only way that variation can arise within the species.
- A mutation may result in a changed trait that confers a survival advantage because it makes an organism more suited to its environment.
- Variation between individuals that reproduce sexually may also occur due to
  - crossing over of sections of maternal and paternal chromosomes during meiosis
  - the independent assortment of the chromosomes into the gametes during meiosis
  - the random combination of gametes that fuse together during fertilisation
  - the random selection of a particular mate.
- Genetic drift (changes due to chance events), gene flow (immigration and emigration), and natural selection can have an impact on allele frequencies and, hence, variation within populations.
- The use of reproductive technologies such as artificial insemination, IVF and cloning has the potential to unbalance natural levels of biodiversity.

The evolution revolution and natural selection

- Alfred Wallace and Charles Darwin are jointly credited with developing the theory of evolution.
- Natural selection is the mechanism through which evolution occurs and refers to the selection of particular phenotype (variation) within a population due to biotic and/or abiotic selection pressures.
- The four key ideas that form the basis of Darwin's theory of evolution by natural selection are as follows.
  - Variation — variation occurs within populations.
  - Struggle for survival — individuals within the population compete for the same resources.
  - Selection — some individuals within the population have adaptations that help them compete successfully under certain selective pressures.
  - Inheritance — successful individuals reproduce and pass their characteristics on to their offspring.

Evolution and speciation

- Speciation is a process by which a new species develops from another.
- An organism's adaptations will aid their survival if the adaptations are suited to the particular environment of the organism and the selection pressures it is subject to.
- Divergent evolution is when new species evolve from a shared ancestral species. Over time, these species diverge as they develop different characteristics due to different selection pressures.
- Adaptive radiation is when divergent evolution of one species results in the formation of many species that are adapted to a variety of environments.
- Convergent evolution is when unrelated species develop similar features due to their exposure to similar selection pressures.
- All environments change over time. If they change too rapidly, the genes required for survival in the changed environment may not be present in the gene pool and that species may become extinct.
- Over the last 100 years, the natural habitats of many species have been changed so significantly that they have not possessed the genetic variation to be able to adapt to the new conditions — many species have, therefore, died out.

Biogeography, the fossil record and evidence for evolution

- Evidence for the theory of evolution includes the fossil record, biogeography, comparative anatomy, comparative embryology and molecular biology (DNA sequences and amino acid sequences).
- Some types of evidence can provide information about shared common ancestors.
- The fossil record shows how different species have lived, survived and become extinct, and how species have changed over time, while fossil layers allow relative dating of fossils.
- Biogeography supports the idea that each species evolved in one location and then spread out to other areas because closely related species are distributed across continents that were once joined together.
- Homologous structures are body structures that can perform a different function but have a similar structure (for example, the vertebrate pentadactyl limb) due to their evolutionary origin, such as a shared common ancestor.
- Comparative embryology is where a similarity of features during stages of embryonic development can be seen due to shared common ancestors.
- Comparing the DNA sequences and amino acid sequences of proteins between organisms allows for similarities and differences to be used to determine how closely the organisms are related to each other.

Origin of whose species?

- Humans did not evolve from apes or monkeys. Evidence suggests, however, that we do share a common ancestor.
- Humans, orang-utans, gorillas and chimpanzees all belong to the primate order of classification.

3.16.2 Key terms

absolute age number of years since the formation of a rock or fossil

absolute dating determining the age of a fossil and the rock in which it is found using the remaining amount of unchanged radioactive carbon

adaptation a feature that aids in the survival of an organism

adaptive radiation when divergent evolution of one species results in the formation of many species that are adapted to a variety of environments

alleles alternative forms of a gene for a particular characteristic

allopatric a type of speciation where populations are separated by a geographical barrier

analogous structures body structures that perform a similar function but may not have a similar basic structure

angiosperms plants that have flowers and produce seeds

artificial selection the process in which humans breed animals or plants in such a way to increase the proportion of desired traits

binomial system of nomenclature system devised by Carolus Linnaeus giving organisms two names, the genus and another specific name

biodiversity total variety of living things on Earth

biogeography geographical distribution of species

carbon dating a radiometric dating technique that uses an isotope of carbon-14 to determine the absolute age of fossils

catastrophism the theory that the Earth was changed only by sudden catastrophes rather than evolutionary processes

chloroplasts membrane-bound organelles which are the site of photosynthesis

chromosomes tiny thread-like structures inside the nucleus of a cell that contain the DNA that carries genetic information

coevolution the process in which two species evolve in partnership so that they depend on each other

comparative anatomy exploring similarities and differences in the anatomical structures of various species

comparative embryology exploring similarities and differences between embryos of various species

continental drift the theory that the continents of Earth have moved to different locations over time

convergent evolution tendency of unrelated organisms to acquire similar structures due to similar environmental pressures

crossing over exchange of alleles between maternal and paternal chromosomes

deforestation the process of clearing trees to convert the land for other uses

divergent evolution when a population is divided into two or more new populations that are prevented from interbreeding

DNA hybridisation a technique that can be used to compare the DNA in different species to determine how closely related they are

ecosystem community of living things that interact with each other and with the environment in which they live

emigration a type of gene flow in which an individual leaves a population

endosymbiosis a process that describes the evolutionary origin of mitochondria and chloroplasts within eukaryotic cells

endosymbiotic theory a theory that can be used to describe the evolutionary origin of mitochondria and chloroplasts in eukaryotic cells

eras divisions of geological time defined by specific events in the Earth's history, divided into periods

eukaryotic cells cells that possess membrane-bound organelles such as a nucleus and mitochondria; e.g. animals, plants, fungi and protoctistans

evolution the process in which traits in species gradually change over successive generations

extinction complete loss of a species when the last organism of the species dies

fault a break in a rock structure causing a sliding movement of the rocks along the break

fold a layer of rock bent into a curved shape, which occurs when rocks are under pressure from both sides

fossils evidence of life in the past

gametes reproductive or sex cells such as sperm or ova

gene flow the movement of individuals and their alleles between populations

gene pool the total genetic information of a population, usually expressed in terms of allele frequency

genetic diversity variation in genes between members of the same species

genetic drift changes in allele frequency due to chance events such as floods and fires

Gondwana one of the continents formed when Pangaea broke up, part of which became Australia

gradualism the theory that suggests the Earth's geological features were due to the cumulative product of slow but continuous processes

gymnosperms plants that produce seeds in woody cones

half-life time taken for half the radioactive atoms in a sample to decay; that is, change into atoms of a different element

homologous structures body structures that can perform a different function but have a similar structure due to their evolutionary origin

homology similar characteristics that result from common ancestry

immigration a type of gene flow in which an individual enters a population

introduced species a species not native to an ecosystem brought in from another ecosystem

isotopes atoms of the same element that differ in the number of neutrons in the nucleus

kleptoplasts captured plastids

kleptoplasty a process in which one organism captures the plastids from another organism and integrates them into its cellular structure

Laurasia one of the continents formed when Pangaea broke up

meiosis cell division process that results in new cells with half the number of chromosomes of the original cell

mitochondria membrane-bound organelles where cellular respiration occurs

molecular biology the study of the structure and composition of molecules within a cell

molecular clock a technique that uses known mutation rates of biomolecules to determine the time two species diverged

mutation change to DNA sequence, at the gene or chromosomal level

natural selection process in which organisms better adapted for an environment are more likely to pass on their genes to the next generation

palaeontology study of organisms of the geological past as represented by their fossil remains

Pangaea a giant continent that existed 200 million years ago and broke into two parts called Laurasia and Gondwana

periods subdivisions of geological time, divided into epochs

phyletic evolution when a population of a species progressively changes over time to become a new species

plate tectonics theory describing the movement of parts of the Earth's crust, called plates, and explaining the events at the boundaries between the plates

population members of one species living together in a particular place at the same time

potassium–argon dating a radiometric dating technique based on the measure ratio of potassium-40 to argon-40

prokaryotic cells cells that do not have a nucleus or other membrane-bound organelles; e.g. bacteria

radiometric dating a technique in which radioactive substances are used to calculate the age of rocks or dead plants and animals

relative age age of a rock compared with the age of another rock

relative dating method of dating that determines the age of a rock layer by relating it to another layer using superposition and the fossils contained

selective agents the different living (biotic) and non-living (abiotic) agents that influence the survival of organisms

selective pressures factors that contribute to selecting which variations will provide the individual with an increased chance of surviving over others

speciation formation of new species

species taxonomic unit consisting of organisms capable of mating and producing viable and fertile offspring

species diversity the number of different species within an ecosystem

sympatric a type of speciation where populations are separated by a barrier that is not geographical

stromatolites layered rock structures formed in shallow water over long periods of time

uniformitarianism theory a theory based on the concept that the Earth is changed by natural forces that occur gradually over time

variation differences between cells or organisms

vestigial structures structures with no apparent function that are remnants from a past ancestor

on Resources

Digital documents	Key terms glossary (doc-35069)
eWorkbooks	Study checklist (ewbk-6603) Literacy builder (ewbk-6604) Crossword (ewbk-6606) Word search (ewbk-6608)
Practical investigation eLogbook	Topic 3 Practical investigation eLogbook (elog-0745)

3.16 Exercise

learnON

To answer questions online and to receive **immediate feedback** and **sample responses** for every question, go to your learnON title at www.jacplus.com.au.

Select your pathway

LEVEL 1	LEVEL 2	LEVEL 3
Questions	Questions	Questions
1, 2, 5, 7, 13	4, 6, 8, 10, 12, 15	3, 9, 11, 14, 16, 17

Remember and understand

1. Identify whether the following statements are true or false. Rewrite false statements to make them true.
   a. As you move from kingdoms to species, there are fewer differences between the members of the group.
   b. Organisms of the same species resemble each other and can interbreed to produce fertile offspring.
   c. In binomial nomenclature, the name of each species is made up of two words, with the genus name beginning with a lower-case letter and the descriptive name beginning with a capital letter.
   d. The variation of phenotypes within populations has contributed to the survival of our species.
   e. Radiometric dating determines the age of a fossil and the rock in which it is found based on the rate of decay of particular isotopes.
   f. DNA hybridisation is a technique used to compare the similarity of DNA.
   g. Biogeography relates to the geographical distribution of species.
   h. Gene flow describes change in variation within populations due to chance events.
   i. Speciation involves the loss of a species.
   j. An adaptation is a special characteristic or feature that improves an organism's chance of surviving in its environment.
2. Select the missing term from the following list to complete the sentence.
   - protein
   - selective
   - population
   - sperm
   - germline
   - frequency
   - phenotypes
   - DNA
   - struggle
   - increasing
   - evolution
   - new

   a. Genetic diversity is important because it codes for variations of_____, some of which may better suit the individual organism to a particular environment than others,_____ its chances of survival.
   b. A change in the genetic code in _____ can lead to a change in the _____ that is coded for and produced by that segment of DNA, which can change the organism's characteristics.
   c. Genetic variation within populations can be referred to in terms of the _____ of particular alleles within the population, and the source of new alleles are mutations that occur in _____ cells (such as _____ and eggs).
   d. Over time and many generations, if a particular variation continues to provide a _____ advantage, the number of individuals within a _____ that show the favourable variation will increase.
   e. Variation, _____ for existence, selective advantage and inheritance of advantageous variations form the basis for the theory of _____ by natural selection and also provide and explanation for how _____ species arise.
3. Recall the names or terms for the following.
   a. The scientific name for humans
   b. A type of evolution in which organisms face similar selective pressures and so evolve similar traits
   c. The southern supercontinent
   d. Person's name included in a system of nomenclature
   e. Around 30 of these make up the surface of the Earth
   f. A permanent change in DNA
   g. The type of dating that assumes that lower layers of rock are older than the ones above
   h. The rank between phylum and order
   i. Members of the same species living together in the same place at the same time
   j. Body structures that perform a different function but have a similar basic structure due to a shared common ancestry

4. Match the following terms to their definitions.

Term	Definition
a. Variation	A. The process by which the individuals with the most advantageous variation survive and reproduce more successfully than others
b. Fossil	B. A special characteristic that improves an organism's chance of surviving in an environment
c. DNA hybridisation	C. The range of structural and behavioural differences in a species
d. Comparative anatomy	D. Evidence of past life
e. Convergent evolution	E. Structures that may look similar due to comparable selection pressures rather than shared ancestry
f. Competition	F. A technique used to compare the similarity of DNA
g. Biodiversity	G. The struggle for resources between members of the same species
h. Natural selection	H. The geographical distribution of species
i. Radiometric dating	I. Comparing the structure of organisms
j. Clone	J. A process by which unrelated organisms living in similar environments develop similar features
k. Adaptation	K. A technique that uses measurements of isotopes to determine the age of rocks and fossils
l. Biogeography	L. Variation among organisms at the ecosystem, species and gene level
m. Analogous structures	M. The process in which organisms with particular features are selected and bred together
n. Artificial selection	N. A genetically identical organism
o. Protein	O. Made up of amino acids

5. Complete the following table, outlining differences between analogous and homologous structures.

TABLE Comparing analogous and homologous structures

	Analogous structures	Homologous structures
Structure (similar or different)		
Function (similar, different or either)		
Selective pressures (similar or different)		
Type of evolution (convergent or divergent)		
Origin (common ancestor or independent)		

6. Sequence the following into the correct evolutionary order.
   a. Flowering plants evolve
   b. Early dinosaurs evolve
   c. Mammals, flowering plants, insects, fish and birds dominate
   d. Bacteria evolve
   e. All living things are in the ocean; massive increase in multicellular organisms
   f. Most dinosaurs become extinct
   f. Greatest mass extinction of all time
   h. Dinosaurs dominate the planet

7. Outline the steps in which natural selection brings about genetic change in a population.
8. Distinguish between the following terms.
   a. Speciation and natural selection
   b. Divergent and convergent evolution
   c. Primates and hominins
   d. Genetic variation and species variation
   e. Crossing over and independent assortment

Apply and analyse

9. Examine the figure provided and identify the epoch in which the following occurred.
   a. Aborigines arrived in Australia
   b. The first marsupials appeared in Australia
   c. Swimming and flying mammals appeared
   d. The dinosaurs became extinct

TABLE Mammals and marsupials observed in different epochs

Some marsupial fossil finds and events		Epoch (millions of years ago)		Major mammal events
Present	Cenozoic era	**HOLOCENE 0.01–present**	Quaternary period	Humans investigate Earth's history
Most of the large Pleistocene marsupials became extinct about 15 000–30 000 years ago.		**PLEISTOCENE 1.64–0.01 mya**		Aborigines arrived in Australia about 55 000 years ago.
Many giant browsing marsupials became extinct; there were grazing kangaroos and lots of diprotodons.		**PLIOCENE 5.2–1.64 mya**	Tertiary period	*Homo habilis*, the earliest known human, appeared in East Africa.
Primitive marsupial 'mice' and 'tapirs' were found at Lake Eyre, South Australia, and diprotodons at Bullock Creek, Northern Territory.		**MIOCENE 23.5–5.2 mya**		Lots of marsupial mammals were living in Australia and South America.
First Australian marsupials occurred about 23 million years ago. Fossils of diprotodons and a relative of the pygmy possum were found in Tasmania.		**OLIGOCENE 35.5–23.5 mya**		First marsupials appeared in Australia. First primates appeared.
Lots of marsupial fossils of this age were found in South and North America.		**EOCENE 56.5–35.5 mya**		Swimming and flying mammals appeared.
Dinosaurs became extinct about 65 million years ago.		**PALAEOCENE 65–56.5 mya**		More mammals appeared after dinosaurs became extinct.

10. Refer to the animal kingdom evolutionary tree provided to answer the following questions.
    a. Identify which animal group (or phylum) is most closely related to the Chordata.
    b. Identify which is more closely related to the Mollusca phylum: Arthropoda or Nematoda?
    c. Do you think that Platyhelminthes would have more or less in common with Annelida than with Cnidaria? Justify your response.
    d. Explain the significance of adaptations of organisms in relation to their survival.
11.

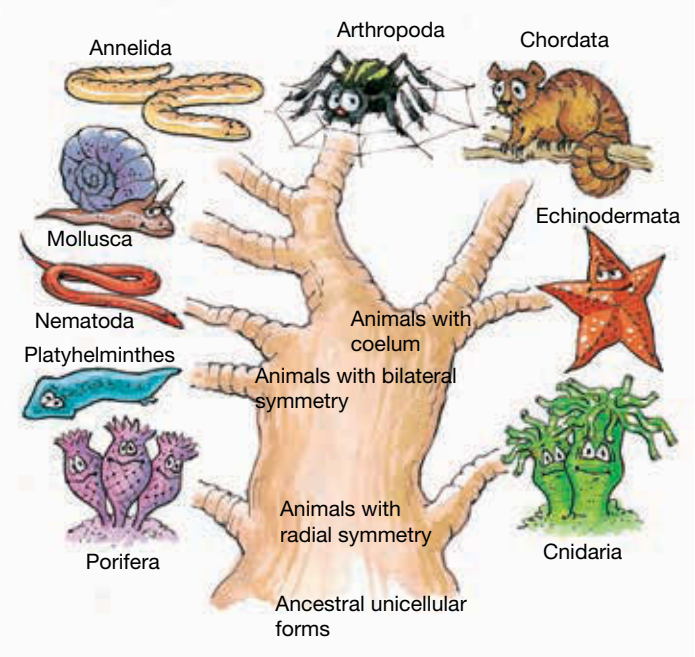

Outline the difficulties that the following scientists had in being able to express their scientific opinions because of society during their lifetime.
    a. Gregor Mendel
    b. Jean- Baptiste de Lamarck
    c. Charles Darwin

Evaluate and create

12.

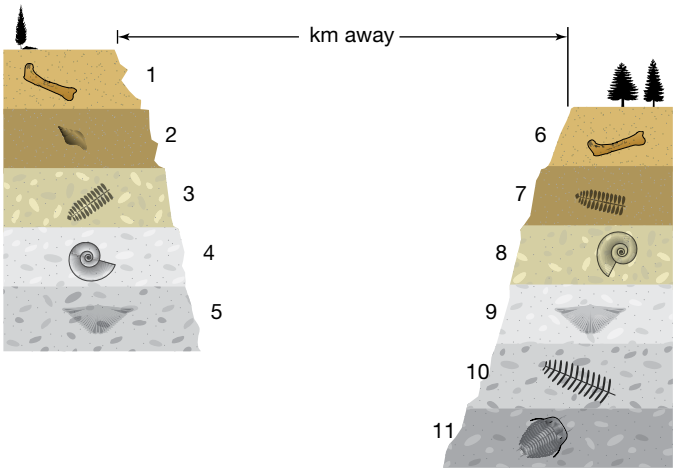

Examine the diagram provided showing the strata of rock, and deduce the answers to the following questions.
    a. Write down the names of the fossils in order from youngest to oldest.
    b. Which layer is the same age as layer 3, layer 4 and layer 5 respectively? How can you tell?
    c. Out of all the fossil layers numbered 1–11, which layer is oldest?

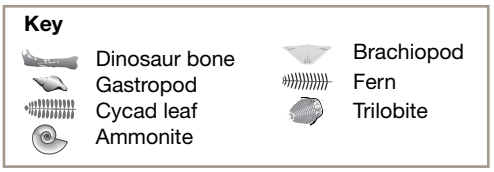

13.

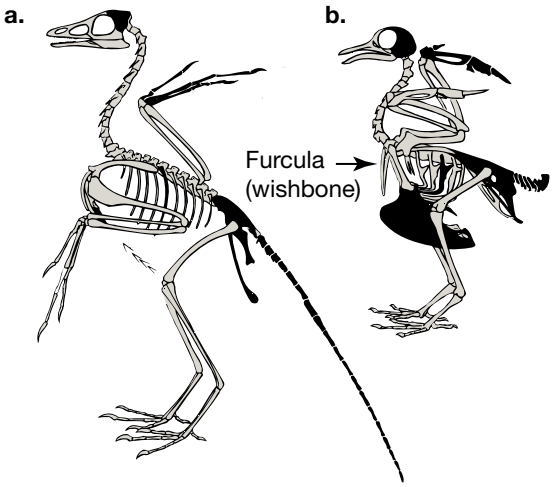

Examine the figures of the **a.** *Archaeopteryx* and **b.** a modern flying bird.
    a. How are they similar?
    b. How are they different?
    c. Suggest reasons for the similarities and differences.

14. SIS A 2006 study showed that, because Australia had banned the use of one particular group of new antibiotics (the fluoroquinolones) in livestock, the level of resistance to the human antibiotic cyprofloxacin was only 2 per cent. In countries where these antibiotics are used in livestock, the human resistance level is around 15 per cent. Explain these findings.
15. When Darwin visited the Galápagos Islands, he found that longer-beaked species of finches were found in areas where insects were plentiful and shorter-beaked finches were found where seeds were the main food source. Explain this observation using the theory of evolution by natural selection.
16. Are humans still evolving? Outline your reasons and provide evidence to justify your response.
17. Biologists make inferences about evolutionary relationships based on comparative anatomy. Molecular biology techniques such as DNA hybridisation and protein sequencing may support or contradict these inferences. Explain how molecular biology techniques can be used to work out evolutionary relationships.

Fully worked solutions and sample responses are available in your digital formats.

on Resources

eWorkbook Reflection (ewbk-3038)

teachon

Test maker
Create customised assessments from our extensive range of questions, including teacher-quarantined questions.
Access the assignments section in learnON to begin creating and assigning assessments to students.

RESOURCE SUMMARY

on Resources

Below is a full list of **rich resources** available online for this topic. These resources are designed to bring ideas to life, to promote deep and lasting learning and to support the different learning needs of each individual.

3.1 Overview

eWorkbooks
- Topic 3 eWorkbook (ewbk-6590)
- Student learning matrix (ewbk-6594)
- Starter activity (ewbk-6592)

Video eLesson
- Ancient DNA (eles-1069)

Practical investigation eLogbooks
- Topic 3 Practical investigation eLogbook (elog-0745)
- Investigation 3.1: Exploring relatedness and the last universal common ancestor (elog-0747)

Weblink
- The mysterious origins of life on Earth

3.2 Classification

eWorkbook
- Classification of species (ewbk-6610)

Weblink
- A higher level of classification of all living things

3.3 Biodiversity and variation

eWorkbook
- Variation, biodiversity and adaptations (ewbk-6612)

Video eLesson
- Blue footed booby mating dance (eles-2701)

Weblink
- The five fingers of evolution

3.4 The evolution revolution

Interactivity
- The voyage of the *Beagle* (int-5877)

3.5 Natural selection

eWorkbooks
- Natural selection (ewbk-6618)
- Labelling influences on natural selection (ewbk-6616)

Video eLessons
- Camouflage (eles-2702)
- Natural selection in peppered moths (eles-4233)

Interactivity
- Labelling influences on natural selection (int-8162)

Practical investigation eLogbook
- Investigation 3.2: Modelling natural selection (elog-0749)

Weblinks
- Multidrug-resistant tuberculosis
- Multidrug resistant tuberculosis in Australia and our region
- Resistance in mosquitoes

3.6 Evolution and speciation

eWorkbooks
- Isolation and new species (ewbk-6620)
- Patterns of evolution (ewbk-6622)

Video eLessons
- How a new species evolves (eles-0162)
- These finches are very different but have a common ancestor (eles-2919)

Weblink
- Reproductive barriers

3.7 Geological time and biogeography

eWorkbooks
- Biogeography and flightless birds (ewbk-6624)
- Geological time (ewbk-6626)

Video eLessons
- How did we get here? (eles-1776)
- Supercontinent Pangaea and sea Tetis (eles-2705)

Practical investigation eLogbook
- Investigation 3.3: 4.6 billion years of history (elog-0751)

Weblinks
- Geological time
- Where you walk between two continents at Thingvellir National Park
- The Pangaea pop-up TED Talk
- Plate tectonics and Alfred Wegener

3.8 Yesterday's plants

Weblink
- The Australasian Virtual Herbarium

3.9 Fossils

eWorkbooks
- Ages of fossils (ewbk-6628)
- Fossils (ewbk-6630)

Video eLessons
- Fossilised dinosaur tracks in mud (eles-2706)
- Folds (eles-2707)

Practical investigation eLogbook
- Investigation 3.4: Creating casts of leaves (elog-0753)

Interactivities
- Revelation: 'Fossils' (int-1018)
- How fossils are formed (int-5874)
- Forming daughter isotopes (int-5876)
- Evolution of the horse (int-5878)

Weblink
- Digital atlas of ancient life

3.10 More evidence for evolution

eWorkbook
- Evidence of evolution (ewbk-6595)

Interactivities
- Homologous structures (int-5879)
- DNA hybridisation (int-5880)

Weblinks
- Human evolution: Turning back the clock
- Interactive phylogenetic tree

3.11 Origin of whose species?

Weblinks
- Human lineage through time
- Mysterious human ancestor finds its place
- DNA reveals first look at enigmatic human relative
- Ancient girl's parents were two different human species
- What does it mean to be human?

3.12 Exploring extinction

Video eLessons
- Deforestation (eles-2709)
- Zoos Victoria case study: the eastern barred bandicoot (eles-2468)

Weblink
- How we'll resurrect the gastric brooding frog and the Tasmanian tiger

3.13 Tapestries within our biosphere

Weblink
- Attenborough on *Materpiscis attenbouroughi*

3.15 Project — Natural selection board game

ProjectsPLUS
- Natural selection — the board game! (pro-0112)

3.16 Review

Digital document
- Key terms glossary (doc-35069)

eWorkbooks
- Topic review Level 1 (ewbk-6597)
- Topic review Level 2 (ewbk-6599)
- Topic review Level 3 (ewbk-6601)
- Study checklist (ewbk-6603)
- Literacy builder (ewbk-6604)
- Crossword (ewbk-6606)
- Word search (ewbk-6608)
- Reflection (ewbk-3038)

Practical investigation eLogbook
- Topic 3 Practical investigation eLogbook (elog-0745)

To access these online resources, log on to **www.jacplus.com.au**.

4 Chemical patterns

LEARNING SEQUENCE

4.1 Overview 290
4.2 The periodic table 293
4.3 Electrons, electron configuration and shells 307
4.4 Ionic bonding — Give and take 314
4.5 Covalent bonding — When sharing works best 321
4.6 The reactivity of metals 326
4.7 Finding the right formula 333
4.8 Thinking tools — Concept maps and mind maps 342
4.9 Project — The mystery metal 345
4.10 Review 346

4.1 Overview

Numerous **videos** and **interactivities** are embedded just where you need them, at the point of learning, in your learnON title at www.jacplus.com.au. They will help you to learn the content and concepts covered in this topic.

4.1.1 Introduction

Elements and compounds form everything around us, and are made up of particles known as atoms. To understand the way that chemicals react with each other, you need to take a look inside the atoms of chemical elements. When you do, you can find patterns that help explain the properties of the elements and the way in which elements and compounds behave when they react with each other.

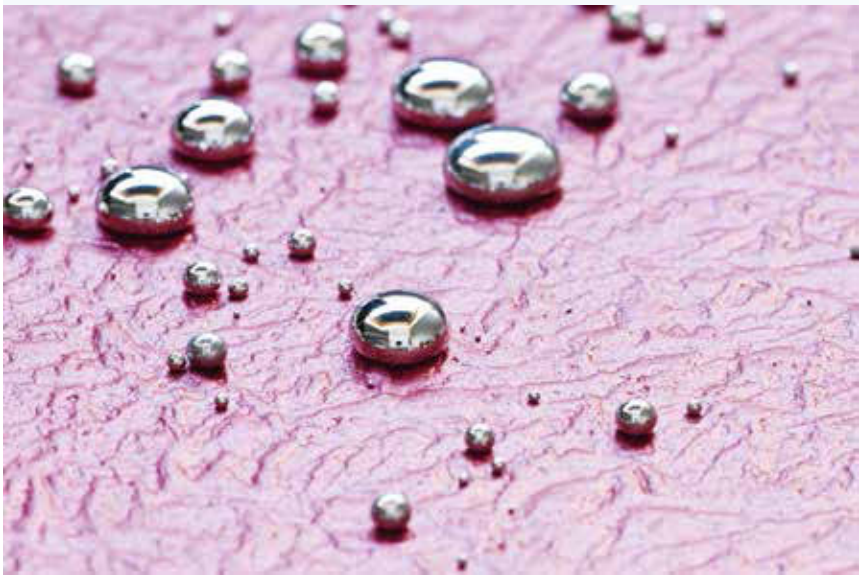

FIGURE 4.1 Mercury has unique properties compared to other metals

One property of elements is their physical state. Nearly all metals follow a distinct pattern and are solids at room temperature. However, one metal, mercury, is an exception to this. The mercury shown in figure 4.1 is a metal, but it has such a low melting temperature that it is a liquid at room temperature.

on Resources

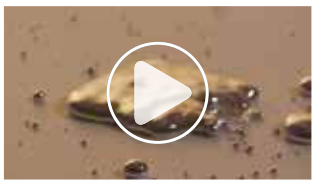

Video eLesson The atom (eles-1775)

Watch this video from *The story of science* about the development of the model of the atom.

4.1.2 Think about chemical patterns

1. Who was Dmitri Mendeleev and how was he able to predict the future?
2. What are metalloids?
3. Why is the petrol used in motor vehicles unleaded?
4. Why do we talk about shells when describing electrons?
5. Why are you more likely to find pure gold on or near the Earth's surface than pure copper or iron?
6. What is the connection between the reactivity of metals and the ancient Roman Empire?

4.1.3 Science inquiry

Inside the elements

Atoms are the building blocks of the chemical **elements**. They are, therefore, also the building blocks of compounds and mixtures. For thousands of years, alchemists and scientists have searched for patterns in the substances that make up the universe. Many of them succeeded to some extent. But the discovery by Lord Rutherford in 1911 that most of the atom was empty space, and subsequent discoveries about the particles inside that atom by Niels Bohr and other scientists, provided the missing links in the patterns.

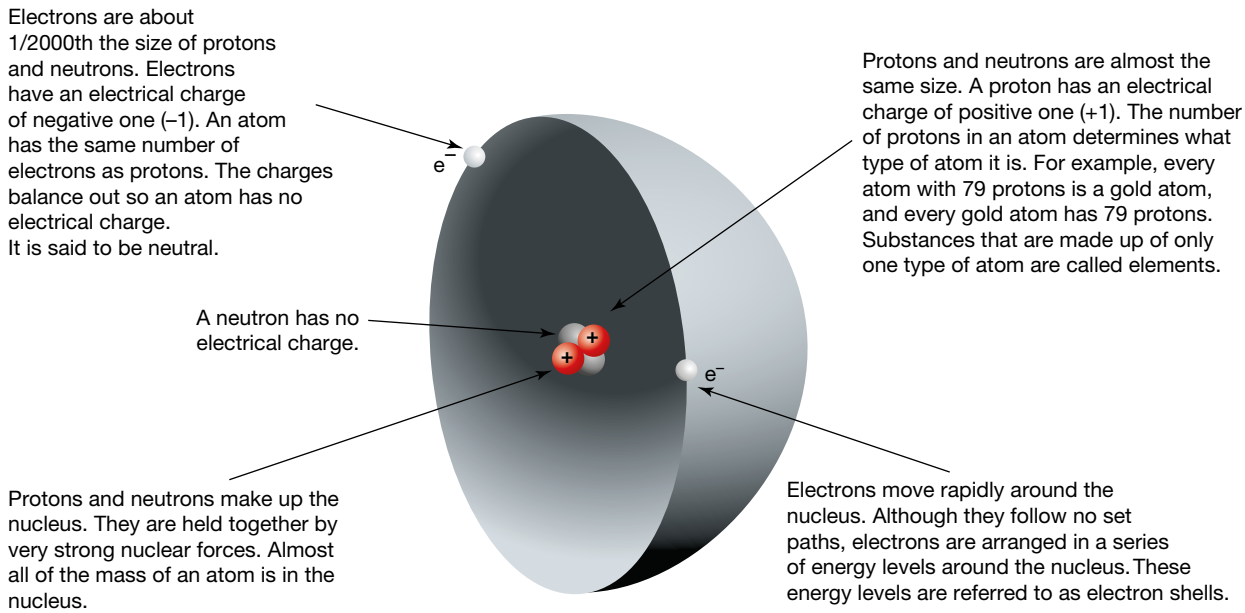

FIGURE 4.2 Parts of the atom

Atoms have the same general structure shown in figure 4.2. The main difference in their structures is in the numbers of each particle within the atom (the sub-atomic particles).

atoms very small particles that makes up all things

elements pure substances made up of only one type of atom

int-5797

elog-0596

INVESTIGATION 4.1

Modelling an atom

Aim

To model an atom and observe what makes up most of an atom

Materials

- 1 hula hoop
- rice grains
- two different coloured pieces of plasticine
- broom and dustpan
- 1 straw
- cotton thread
- sticky tape

Method

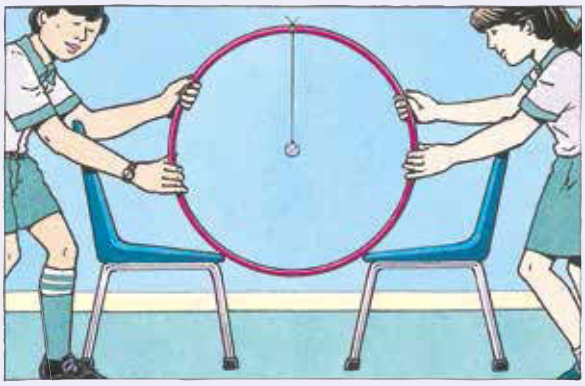

1. Using the two different coloured pieces of plasticine, construct a nucleus of beryllium. Use the periodic table or other research to determine the number of protons and neutrons and use one colour of plasticine to represent protons and another colour to represent the neutrons. The total size of your nucleus should not be much bigger than a ping pong (table tennis) ball.
2. Attach your nucleus to a piece of string, and attach the string to the hula hoop as shown. Ensure the string is long enough so the nucleus is central.
3. From across the room, but within target distance, use the straw as a peashooter to fire rice grains at the nucleus (be very careful to only blow out the rice, and make sure that you do not fire towards other individuals).
4. Count how many grains go right through the hoop and how many hit the nucleus. (*Note:* hits to the cotton thread should be counted as going through the hoop.)
5. Use the broom and dustpan to clean up the mess you've left on the floor.

Results

1. Construct a table to show how many rice grains went through the hoop and how many hit the nucleus.
2. Construct a column graph display both your results and the class results.

Discussion

1. What does the hula hoop represent?
2. Explain how the class results compared to your results.
3. Explain what your results allow you to understand about the structure of an atom.
4. Draw a labelled diagram of the nucleus of beryllium, ensuring you show the correct number of protons and neutrons.
5. How would you calculate the number of electrons in an atom of beryllium?
6. The beryllium atom loses two electrons and becomes an ion. What would you expect the charge of this ion to be?
7. Identify the sub-atomic particle or particles that:
   a. orbit the nucleus
   b. can be found inside the nucleus
   c. has/have no electric charge
   d. has/have a positive electric charge
   e. has/have a negative electric charge
   f. is/are lightest.
8. The atom shown in figure 4.2 belongs to a single chemical element.
   a. What is the atomic number of the element?
   b. Which particles are counted to determine the atomic number of the element?
   c. Identify the element in the diagram.
9. Research and report on the contributions of Lord Rutherford, Niels Bohr and Sir James Chadwick to our knowledge of the atom. Whose model is most similar to the one you constructed?
10. Describe how you might improve your model to show electrons.

Conclusion

Summarise the findings of your investigation, linking this to the structure of an atom.

on Resources

eWorkbooks	Topic 4 eWorkbook (ewbk-4985) Starter activity (ewbk-4987) Student learning matrix (ewbk-4989)
Practical investigation eLogbook	Topic 4 Practical investigation eLogbook (elog-0594)
learnon	Access and answer an online Pre-test and receive **immediate corrective feedback** and **fully worked solutions** for all questions.

4.2 The periodic table

LEARNING INTENTION

At the end of this subtopic you will be able to explain the atomic structure and properties of elements are used to organise them in the periodic table.

4.2.1 The periodic table

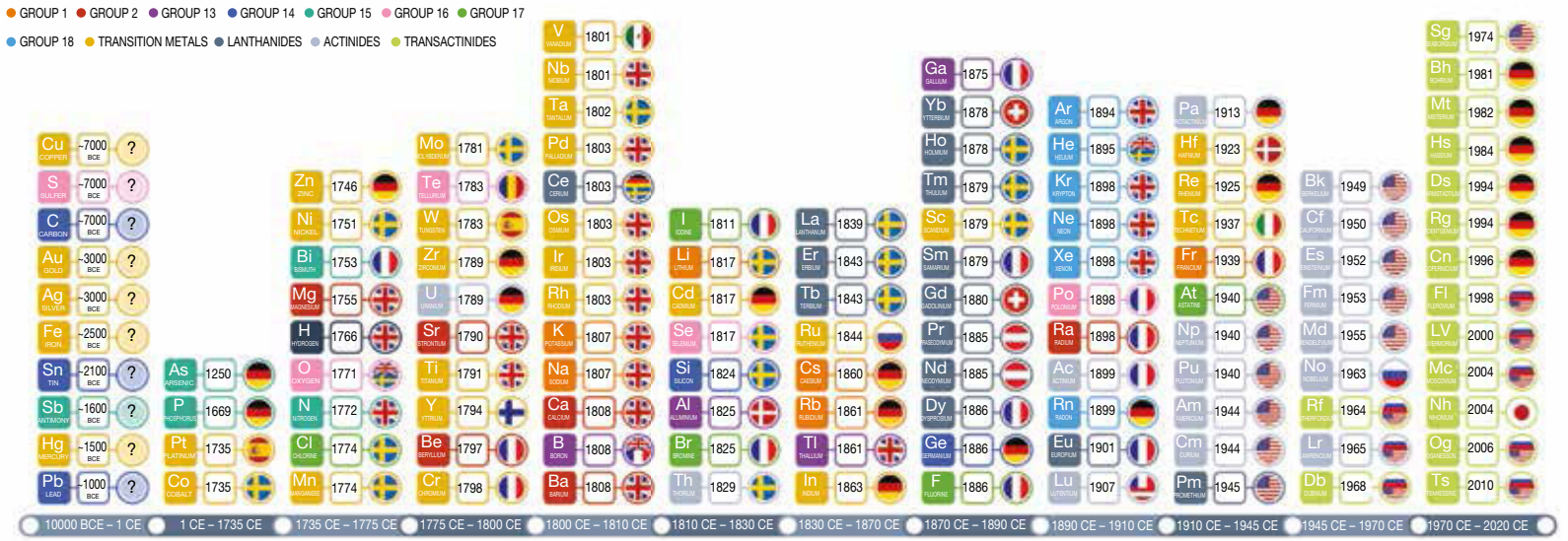

FIGURE 4.3 A timeline of the discovery of elements

Russian chemist Dmitri Mendeleev confidently predicted the properties of the element germanium 15 years before it was discovered. He was able to do this because he and other scientists had arranged all known elements into a set of rows and columns called the **periodic table**. Gaps in the pattern indicated undiscovered elements. The properties of new elements are predicted before their discovery, just as they were in Mendeleev's time. Many new elements are still being discovered today! The discoveries of the different elements is shown in figure 4.3.

The years shown for element discoveries subsequent to those elemets which were known since antiquity are those in which the element in question was isolated for the first time. The flages identify the country in which the discovery was made, rather than the nationality of the discovers (s).

© Andy Brunning/ Compound Interest 2019-www.compondchem.com | Twitter & Instagram: @compoundchem | Facebook: www.facebook.com/compoundchem
This graphic is shared under a Creative Common Attribution-NonCommercial-NoDerivatives licence.
BY NC ND

The periodic table shown in figure 4.4 shows all currently discovered elements. At the time of publication, scientists have reported the discovery of elements with atomic numbers up to 118. The discoveries of four elements (113, 115, 117 and 118) were only confirmed by the International Union of Pure and Applied Chemistry (IUPAC) in 2016.

4.2.2 The patterns emerge

Two thousand years ago, only 10 elements had been identified and only a few more were discovered by the early eighteenth century. During this period, attempts to classify them and identify patterns proved difficult. Much like attempting a jigsaw puzzle when most of the pieces are missing.

periodic table the table listing all known elements, grouped according to their properties and in order of the number of protons in their nucleus

FIGURE 4.4 The periodic table of elements

Alkali metals → Group 1; Alkaline earth metals → Group 2

	Group 1	Group 2	Group 3	Group 4	Group 5	Group 6	Group 7	Group 8	Group 9
Period 1	1 Hydrogen **H** **1.0**								
Period 2	3 Lithium **Li** **6.9**	4 Beryllium **Be** **9.0**							
Period 3	11 Sodium **Na** **23.0**	12 Magnesium **Mg** **24.3**							
Period 4	19 Potassium **K** **39.1**	20 Calcium **Ca** **40.1**	21 Scandium **Sc** **45.0**	22 Titanium **Ti** **47.9**	23 Vanadium **V** **50.9**	24 Chromium **Cr** **52.0**	25 Manganese **Mn** **54.9**	26 Iron **Fe** **55.8**	27 Cobalt **Co** **58.9**
Period 5	37 Rubidium **Rb** **85.5**	38 Strontium **Sr** **87.6**	39 Yttrium **Y** **88.9**	40 Zirconium **Zr** **91.2**	41 Niobium **Nb** **92.9**	42 Molybdenum **Mo** **96.0**	43 Technetium **Tc** **(98)**	44 Ruthenium **Ru** **101.1**	45 Rhodium **Rh** **102.9**
Period 6	55 Caesium **Cs** **132.9**	56 Barium **Ba** **137.3**	57–71 Lanthanoids	72 Hafnium **Hf** **178.5**	73 Tantalum **Ta** **180.9**	74 Tungsten **W** **183.8**	75 Rhenium **Re** **186.2**	76 Osmium **Os** **190.2**	77 Iridium **Ir** **192.2**
Period 7	87 Francium **Fr** **(223)**	88 Radium **Ra** **(226)**	89–103 Actinoids	104 Rutherfordium **Rf** **(261)**	105 Dubnium **Db** **(262)**	106 Seaborgium **Sg** **(266)**	107 Bohrium **Bh** **(264)**	108 Hassium **Hs** **(267)**	109 Meitnerium **Mt** **(268)**

Transition metals

Period 1: 1 Hydrogen **H** **1.0**; 2 Helium **He** **4.0**

Key: Atomic number; Name; Symbol; Relative atomic mass

Alkali metal
Alkaline earth metal
Transition metal
Lanthanoides
Actinoides
Unknown chemical properties
Metalloid
Reactive non-metal
Halide
Noble gas

Lanthanoids

57 Lanthanum **La** **138.9**	58 Cerium **Ce** **140.1**	59 Praseodymium **Pr** **140.9**	60 Neodymium **Nd** **144.2**	61 Promethium **Pm** **(145)**	62 Samarium **Sm** **150.4**	63 Europium **Eu** **151.9**

Actinoids

89 Actinium **Ac** **(227)**	90 Thorium **Th** **232.0**	91 Protactinium **Pa** **231.0**	92 Uranium **U** **238.0**	93 Neptunium **Np** **237.0**	94 Plutonium **Pu** **(244)**	95 Americium **Am** **(243)**

By 1864, approximately 50 elements had been discovered. This allowed two key developments.

1. A British chemist, John Newlands, arranged elements in order of increasing atomic weight and found that every eighth element shared similar properties.
2. In 1869, Mendeleev, building on the work of Newlands and other scientists, discovered a way of organising the elements into rows and columns. This arrangement formed the basis of what we now know as the periodic table.

The elements were arranged into a grid with rows and columns.

- Rows contained elements in order of increasing mass or atomic weight. Mendeleev called the rows of elements **periods**.
- Columns contained families of elements, or **groups**.

This arrangement is called the periodic table because elements with similar properties occur at regular intervals or periods. In a strange twist of fate, German chemist Lothar Meyer, who worked independently of Mendeleev, came up with a similar arrangement of the elements at about the same time.

The observation that the physical and chemical properties of the elements recur at regular intervals when elements are listed in order of atomic weight is known as the **periodic law**.

periods rows of elements on the periodic table

groups columns of the periodic table containing elements with similar properties

periodic law elements with similar properties occur at regular intervals when all elements are listed in order of atomic weight

Noble gases → Group 18

Halogens → Group 17

Non-metals → Group 14

Group 10	Group 11	Group 12	Group 13	Group 14	Group 15	Group 16	Group 17	Group 18
								2 Helium **He** **4.0**
			5 Boron **B** **10.8**	6 Carbon **C** **12.0**	7 Nitrogen **N** **14.0**	8 Oxygen **O** **16.0**	9 Fluorine **F** **19.0**	10 Neon **Ne** **20.2**
			13 Aluminium **Al** **27.0**	14 Silicon **Si** **28.1**	15 Phosphorus **P** **31.0**	16 Sulfur **S** **32.1**	17 Chlorine **Cl** **35.5**	18 Argon **Ar** **39.9**
28 Nickel **Ni** **58.7**	29 Copper **Cu** **63.5**	30 Zinc **Zn** **65.4**	31 Gallium **Ga** **69.7**	32 Germanium **Ge** **72.6**	33 Arsenic **As** **74.9**	34 Selenium **Se** **79**	35 Bromine **Br** **79.9**	36 Krypton **Kr** **83.8**
46 Palladium **Pd** **106.4**	47 Silver **Ag** **107.9**	48 Cadmium **Cd** **112.4**	49 Indium **In** **114.8**	50 Tin **Sn** **118.7**	51 Antimony **Sb** **121.8**	52 Tellurium **Te** **127.6**	53 Iodine **I** **126.9**	54 Xenon **Xe** **131.3**
78 Platinum **Pt** **195.1**	79 Gold **Au** **197.0**	80 Mercury **Hg** **200.6**	81 Thallium **Tl** **204.4**	82 Lead **Pb** **207.2**	83 Bismuth **Bi** **209.0**	84 Polonium **Po** **(210)**	85 Astatine **At** **(210)**	86 Radon **Rn** **(222)**
110 Darmstadtium **Ds** **(271)**	111 Roentgenium **Rg** **(272)**	112 Copernicium **Cn** **(285)**	113 Nihonium **Nh** **(280)**	114 Flerovium **Fl** **(289)**	115 Moscovium **Mc** **(289)**	116 Livermorium **Lv** **(292)**	117 Tennessine **Ts** **(294)**	118 Oganesson **Og** **(294)**

64 Gadolinium **Gd** **157.3**	65 Terbium **Tb** **158.9**	66 Dysprosium **Dy** **162.5**	67 Holmium **Ho** **164.9**	68 Erbium **Er** **167.3**	69 Thulium **Tm** **168.9**	70 Ytterbium **Yb** **173.1**	71 Lutetium **Lu** **175.0**

96 Curium **Cm** **(247)**	97 Berkelium **Bk** **(247)**	98 Californium **Cf** **(251)**	99 Einsteinium **Es** **(254)**	100 Fermium **Fm** **(257)**	101 Mendelevium **Md** **(258)**	102 Nobelium **No** **(255)**	103 Lawrencium **Lr** **(256)**

4.2.3 An educated guess

Mendeleev was so confident about the periodic law that he deliberately left gaps in his periodic table and was able to predict the properties of the unknown elements that would fill the gaps. Mendeleev predicted the existence of germanium, which he called eka-silicon. This element was discovered in 1886, 15 years later. Table 4.1 shows the accuracy of Mendeleev's predictions.

TABLE 4.1 Properties of eka-silicon and germanium

Properties of eka-silicon as predicted by Mendeleev	Properties of germanium, discovered in 1886
A grey metal	A grey-white metal
Melting point of about 800 °C	Melting point of 958 °C
Relative atomic mass of 73.4	Relative atomic mass of 72.6
Density of 5.5 g/cm^3	Density of 5.47 g/cm^3
Reacts with chlorine to form compounds with four chlorine atoms bonded to each eka-silicon atom	Reacts with chlorine and forms compounds in a ratio of four chlorine atoms to every germanium atom

Mendeleev's work led many scientists to search for new elements. By 1925, scientists had identified all 92 naturally existing elements.

The periodic table in figure 4.4 includes the names, **symbols** and **atomic numbers** of all currently known elements. The symbols are a form of shorthand for writing the names of the elements and are recognised worldwide. Some periodic tables describe the properties of each element, including its physical state at room temperature, melting point, boiling point and **relative atomic mass**. Most elements exist as solids under normal conditions and a few exist as gases. Only two elements exist as liquids at normal room temperature — bromine and mercury.

symbols one- or two-letter code(s) used for the elements

atomic number the number of protons in the nucleus of an atom

relative atomic mass a number that compares the mass of atoms to an agreed mass of a carbon-12 isotope

proton a positively charged particle found in the nucleus of an atom

electron very light, negatively charged particle inside an atom that moves around the central nucleus

mass number the number of protons and neutrons in the nucleus of an atom

neutron uncharged particle found in the nucleus of an atom

nucleus the central part of an atom, made up of protons and neutrons

4.2.4 Counting sub-atomic particles

The periodic table is organised on the basis of atomic numbers.

- The atomic number of an element is the number of **protons** present in each atom. Atoms with the same atomic number have identical chemical properties.
- Because atoms are electrically neutral, the number of protons in an atom is the same as the number of **electrons** (protons are positively charged and electrons are negatively charged, so they cancel each other out)
- The **mass number** of an atom is the sum of the number of protons and **neutrons** in the atom (the particles within the **nucleus** of the atom). The number of neutrons in an atom can therefore be calculated by subtracting the atomic number from the mass number.

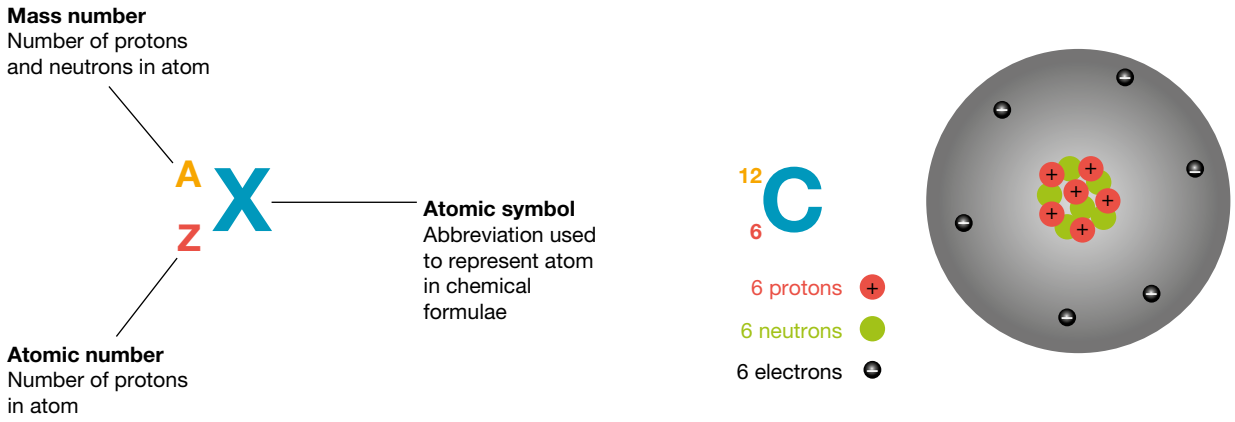

FIGURE 4.5 Notation used for atoms of different elements

The notation for the mass and atomic number is shown in figure 4.5. It shows an example for carbon, which has an atomic number of 6 and a mass number of 12. Because this is an atom, it is electrically neutral, and also has six electrons.

Calculating the number of protons and neutrons in an atom

Where Z is the atomic number and A is the mass number:

A = number of protons + number of neutrons

Z = number of protons

A – Z = number of neutrons

on Resources

eWorkbooks	The structure of the atom (ewbk-5003)
	Periodic table (ewbk-5005)
	Elements and atomic numbers (ewbk-5007)
Digital document	Blank periodic table (doc-34956)
Weblink	Periodic table trends

SCIENCE AS A HUMAN ENDEAVOUR: Lead through history

Lead poisoning was a common occurrence in ancient Rome because the lead the Romans used to make water pipes and cooking utensils slowly dissolved into the water. Acute lead poisoning causes mental impairment and personality changes. The effects are not immediately noticeable, but occur gradually as the amount of lead in the body accumulates. Some historians attribute the strange behaviour of several Roman emperors to lead poisoning.

In the Middle Ages, plates, cups and other drinking vessels were often made from pewter, an alloy of lead and tin. The acids in food and drinks caused lead to leach out and cause poisoning.

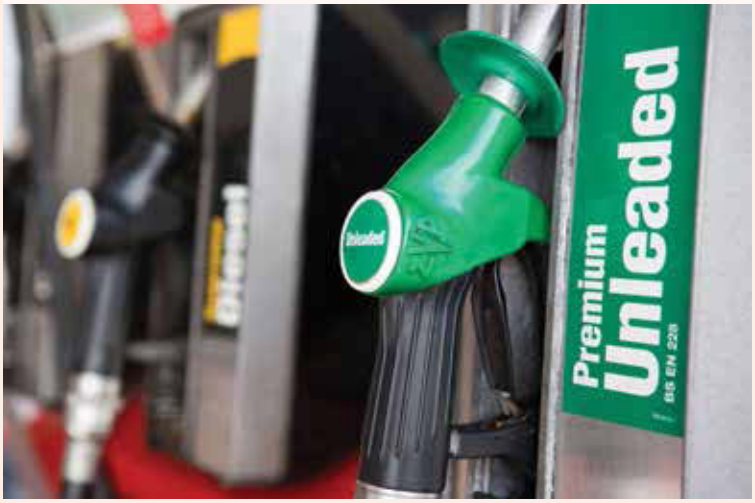

FIGURE 4.6 Unleaded petrol was introduced to Australia in 1986.

Until 1986, lead was added to petrol to stop 'knocking' in car engines. Unleaded fuel allows a catalytic converter to prevent pollutants such as nitrous oxides and carbon monoxide from being emitted. With lead in the petrol, these devices couldn't work. Lead emissions from cars were possibly causing a build-up of lead in humans in built-up areas.

The word *plumber* is derived from the Latin word *plumbum*, meaning 'lead'. Look up the symbol for lead in the periodic table. Where do you think this symbol came from?

4.2.5 How heavy are atoms?

Measuring and comparing the masses of atoms is difficult because of their extremely small size. Chemists solve this problem by comparing equal numbers of atoms, rather than trying to measure the mass of a single atom.

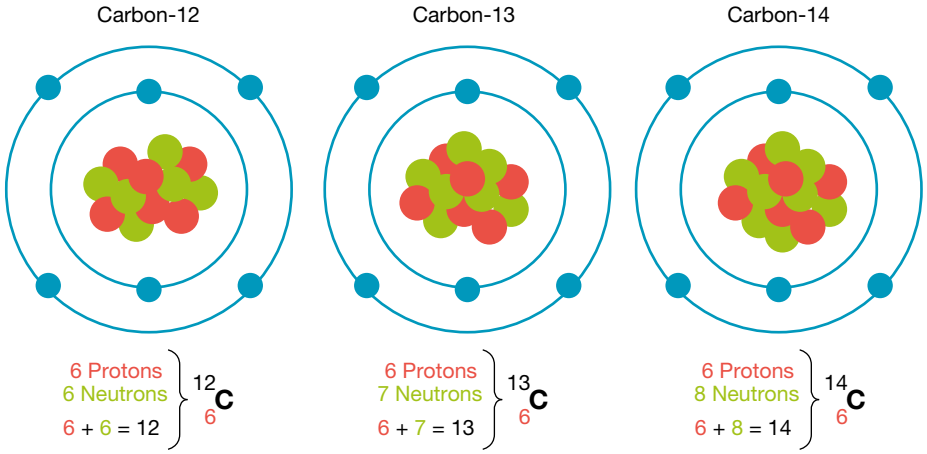

FIGURE 4.7 Examples of different isotopes of carbon

A further problem arises because not all atoms of an element are identical. Although all atoms of a particular element have the same atomic number, they can have different numbers of neutrons. Hence, some elements contain atoms with slightly different masses. Two atoms of the same element with different numbers of neutrons are called **isotopes**.

If you were to take a spoonful of most elements, they would contain a mix of the different isotopes. To determine what an atom would weigh 'on average', the relative abundance and mass of each isotope is used to calculate a **weighted mean**. This number is referred to as the relative atomic mass and is usually not a whole number. The mass number (A) of an element can usually be found by rounding the relative atomic mass.

isotopes atoms of the same element that differ in the number of neutrons in the nucleus

weighted mean the average mass of an element that is calculated from the percentage of each isotope in nature

4.2.6 Families of elements

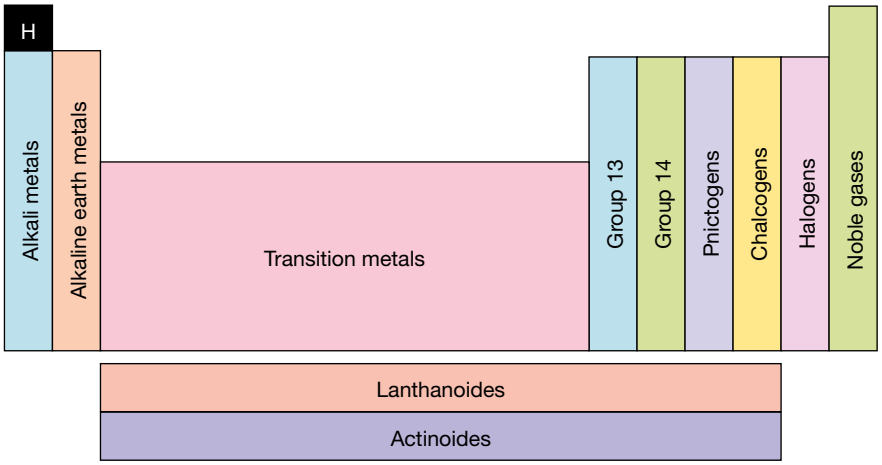

FIGURE 4.8 The named families of elements in the periodic table

The periodic table contains nine groups (or families) of elements, some of which have been given special names, as seen in figure 4.8.

- Group 1 elements are known as **alkali metals**. The alkali metals all react strongly with water to form basic (alkaline) solutions.
- Group 2 elements are referred to as **alkaline earth metals**.
- Group 15 elements are known as pnictogens or the nitrogen family.
- Group 16 elements are knows as chalcogens or the oxygen family.
- Group 17 elements are known as **halogens** (or halides). The halogens are brightly coloured elements. Chlorine is green, bromine is red-brown and iodine is silvery-purple.
- Group 18 elements are known as **noble gases**. The noble gases are inert, meaning they do not readily react with other substances.
- The block of elements in the middle of the table is known as the **transition metal block**.

alkali metals very reactive metals in group 1 of the periodic table

alkaline earth metals reactive metals in group 2 of the periodic table

halogens non-metal elements in group 17 of the periodic table

noble gases elements in the last column of the periodic table that are unreactive

transition metal block a block of metallic elements in the middle of the periodic table

4.2.7 Metals, non-metals and metalloids

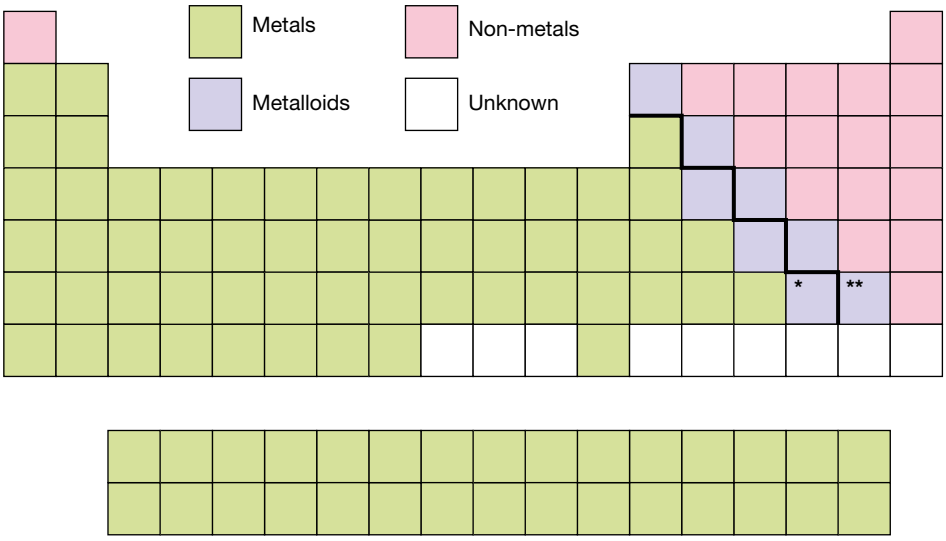

The line that zigzags through the periodic table (as seen in figure 4.9) separates the **metals** from the **non-metals**. About three-quarters of all elements are classified as metals, which are found on the left-hand side of the table. The non-metals are found on the upper right-hand side of the table. Eight elements that fall along the line between metals and non-metals have properties belonging to both. They are called **metalloids**.

FIGURE 4.9 The periodic table can be broken into metals, non-metals and metalloids. Polonium (*) and astanine (**) are sometimes disputed as being metalloids.

Some of the newly discovered elements are yet to have their properties exactly determined, but based on the periodic table, predictions can be made as to their likely properties. Due to having extremely short half-lives, it is difficult to confirm their exact properties.

Metals

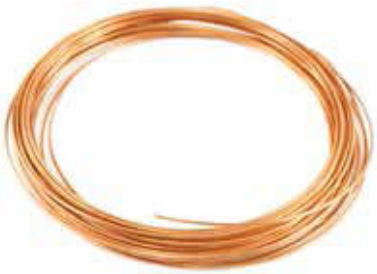

FIGURE 4.10 Copper wire exhibits many common metallic properties.

Metals (with the exception of mercury) have several features in common.

- They are solid at room temperature.
- They can be polished to produce a high shine or **lustre**.
- They are good **conductors** of electricity and heat.
- They can all be beaten or bent into a variety of shapes. We say they are **malleable** (the word malleable comes from the Latin word *malleus*, meaning 'hammer').
- They can be made into a wire. We say they are **ductile**.
- They usually melt at high temperatures. Mercury, which melts at –40 °C, is one exception.

metals elements that conduct heat and electricity and are shiny solids that can be made into thin wires and sheets

non-metals elements that do not conduct electricity or heat and usually have lower boiling and melting points than metals

metalloids elements that have features of both metals and non-metals

lustre the shiny appearance of many metals

conductors materials that allow electric charge to flow through them

malleable able to be beaten, bent or flattened into shape

ductile capable of being drawn into wires or threads; a property of most metals

on Resources

Video eLesson The unusual properties of mercury (eles-4184)

Non-metals

Only 22 of the elements are non-metals. At room temperature, eleven of them are gases, ten are solid and one is liquid. The solid non-metals have most of the following features in common.

- They cannot be polished to give a shine like metals; they are usually dull or glassy.
- They are **brittle**, which means they shatter when they are hit.
- They cannot be bent into shape.
- They are usually poor conductors of electricity and heat.
- They usually melt at low temperatures.
- Many of the non-metals are gases at room temperature.

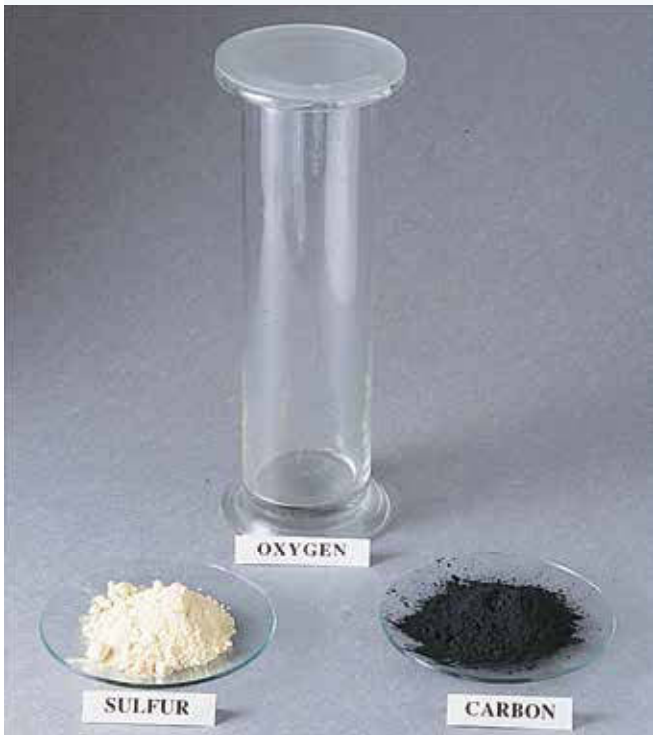

FIGURE 4.11 Common examples of non-metals are sulfur, carbon and oxygen.

Metalloids

Some of the elements in the non-metal group look like metals. One example is silicon. While it can be polished like a metal, silicon is a poor conductor of heat and electricity and cannot be bent or made into wire. Elements that have features of both metals and non-metals are called metalloids. There are eight metalloids altogether: boron, silicon, arsenic, germanium, antimony, polonium, astatine and tellurium.

Polonium (* in figure 4.9) is sometimes disputed, and is sometimes classed as a metal rather than a metalloid. Astanine (** in figure 4.9) can also be classified as a halogen in the non-metal group. Astanine is the rarest occurring natural element in the Earth's crust and, due to rapid decay, the exact properties are not known.

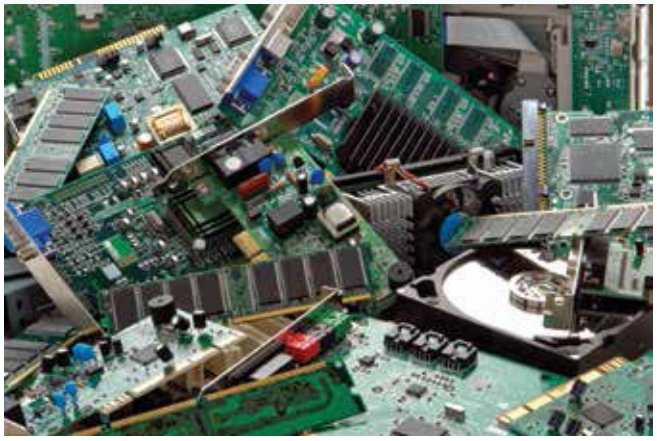

FIGURE 4.12 Metalloids are important materials often used in electronic components of computer circuits.

DISCUSSION

Silicon is used to make computer chips. This is the reason why the home of the technology industry in California is called Silicon Valley. Computer chips are wafers of silicon with grooves cut in them for electrons to flow through, called circuits.

- What properties of silicon make it ideal for making computer chips?
- In pursuit of faster computers, manufacturers are trying to fit more circuits onto the same sized chip of silicon. Is there a limit to how many circuits can be cut into a chip? If so, why?

brittle breaks easily into many pieces

elog-0598

INVESTIGATION 4.2

Chemical properties of metals and non-metals

Aim

To investigate and compare the chemical properties of metals and non-metals

Materials

- safety glasses, gloves and laboratory coat
- 1 mol L^{-1} hydrochloric acid
- water
- magnesium
- iron filings
- copper filings
- sulfur powder
- universal indicator
- 4 test tubes
- 4 gas jars filled with oxygen gas
- 4 deflagrating spoons
- dropping pipette
- spatula
- Bunsen burner, heatproof mat and matches

Method

Before you begin write a hypothesis for each reaction, ask yourself what you expect to observe for the metals and the non-metals in each of the reactions.

CAUTION

The heating part of this experiment should be done in a fume cupboard. Safety glasses, gloves and laboratory coats must be worn at all times. Do not look at the flame during the investigation.

Part A: Reactions with hydrochloric acid

1. Place a small quantity of magnesium in a test tube.
2. Add about 2 mL of hydrochloric acid.
3. Record your observations in a suitable table in your results.
4. Repeat the above steps with iron filings.
5. Repeat the above steps with copper filings.
6. Repeat the above steps with sulfur powder.

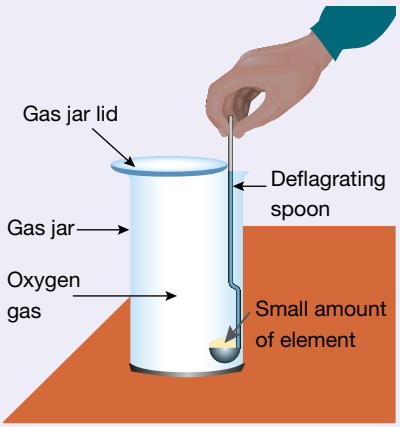

Part B: Burning substances in oxygen

1. Place a small amount of magnesium in a deflagrating spoon and heat it. Do not look directly at the flame.
2. When hot, place it into the gas jar full of oxygen gas (as shown).
3. Record your observations in a suitable table in your results.
4. Repeat the above steps using iron filings.
5. Repeat the above steps using copper filings.
6. Using a fume cupboard, observe a demonstration done by your teacher of the preceding steps using sulfur.

Part C: Determining pH

1. Tip the substance from the deflagrating spoon into the jar. Add about 10 mL of water to each jar from part B and carefully shake. (Alternatively, you can use an additional beaker for this step.)
2. Add 3 drops of universal indicator.
3. Record colour and determine the pH of the solution.
4. Repeat for each substance. Your teacher will demonstrate this for sulfur.

Results

Collect qualitative data for this investigation. (Examples of qualitative data include a colour change, production of a gas, a substance disappearing or changing state, an odour or production of heat.) Ensure you gather data before, during and after each process as outlined in the following examples. These changes are clues as to the chemical processes that are occurring.

TABLE Observations that should be made in this investigation

Before	During	After
Observations of substances (reactants) before the experiment	Observations of substances (reactants and products) during the experiment	Observations of substances (reactants and products) after the experiment

Copy this qualitative data table to record your data.

TABLE Observations of the reaction of different elements for the three different tests

Part	Substance	Before	During	After
A	Magnesium			
	Iron filings			
	Copper filings			
	Sulfur			
B	Magnesium			
	Iron filings			
	Copper filings			
	Sulfur			
C	Magnesium			
	Iron filings			
	Copper filings			
	Sulfur			

Discussion

1. Use the periodic table to determine which of the elements tested were metals and which were non-metals.
2. Describe any differences between the effect of acids on metals and non-metals.
3. Describe what happened when the metals and non-metals reacted with oxygen.
4. The metal or non-metal oxides formed in the gas jars dissolved in water to form acidic and basic solutions. What type of solution did the metals form? What type of solution did the non-metals form?

Conclusion

Write a clear conclusion summarising the findings in this investigation around the properties of metals and non-metals, linking back to the aim and your hypotheses.

elog-0600

INVESTIGATION 4.3

Comparing the properties of two metal families

Aim

To investigate and compare the chemical properties of metals from two different groups of the periodic table

Materials

- small samples of magnesium, iron, calcium and copper
- 'rice grain' equivalent amounts of calcium chloride, magnesium chloride, iron chloride and copper chloride
- spatula
- 5 test tubes and a test-tube rack
- 2-volt power supply
- 3 connecting leads
- 2 alligator clips
- light globe and holder)
- 2 mol L^{-1} hydrochloric acid
- water
- matches
- stirring rod
- safety glasses, gloves and laboratory coat

CAUTION

Safety equipment should be worn for the duration of this experiment.

Any experiments that include calcium metal are recommended to be performed as a demonstration by your teacher in a fume cupboard. Calcium metal is highly reactive. It should only be conducted using very small quantities.

Method

1. Design a table to record your results for this investigation. Predict the properties of the different metals before you begin.
2. Describe the physical state (solid, liquid or gas) of each element.
3. Describe the physical appearance of each element.
4.

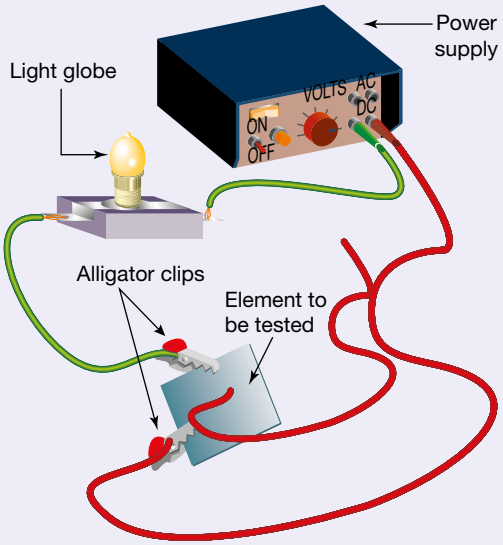

Set up the circuit as shown and determine whether each of the elements conducts electricity.
5. Determine whether any of the elements react with water by placing a small sample in 2 mL of water in a test tube. Calcium should be completed as a demonstration by your teacher. Record any changes that occur in your table.
6. Determine whether the metals react with acid by placing a small sample of each metal in 1 mL of 2 mol L^{-1} hydrochloric acid in a test tube. If a gas is produced, test it by holding a lit match at the mouth of the test tube. Make sure the test tube is pointed away from you.
   - If hydrogen is present, you will hear a 'pop'.
   - If oxygen is present, the match should burn more brightly.
   - If carbon dioxide is present, the match should go out.
7. Add a small amount of each of the metal compounds (magnesium chloride, calcium chloride, iron chloride and copper chloride) to 5 mL of water. Comment on their solubility and the colour of any solution made.

Results

Record the results of each of the observations in an appropriate table.

Discussion

1. What are the properties of copper and iron? Are there any similarities?
2. What are the properties of calcium and magnesium? Are there any similarities?
3. List the metals in order of reactivity with water and acids. List them from most reactive to least reactive.
4. Were there any differences between solubilities of the metal compounds or the colours of the solutions they formed? Describe these differences.
5. What could you infer about the properties of elements in the same group? Give reasons for your answer.

Conclusion

Write a clear conclusion, summarising the key findings of your investigation with reference to the aim and the predictions you made.

4.2.8 Following a trend

The periodic table has a number of repeating patterns. The most obvious is the change from metals on the left of each period to non-metals on the right. Other patterns exist in the physical and chemical properties of elements in the same group or period. Some of these trends are shown in table 4.2.

TABLE 4.2 Patterns in the periodic table

Characteristic	Pattern down a group	Pattern across a period
Atomic number and mass number	Increases	Increases
Atomic radius	Increases	Decreases
Melting points	Decreases for groups 1 to 5 and increases for groups 15 to 18	Generally, increases then decreases
Reactivity	Metals become more reactive and non-metals become less reactive	High reactivity that decreases and then increases; group 18 elements are inert and do not react
Metallic character	Increases	Decreases

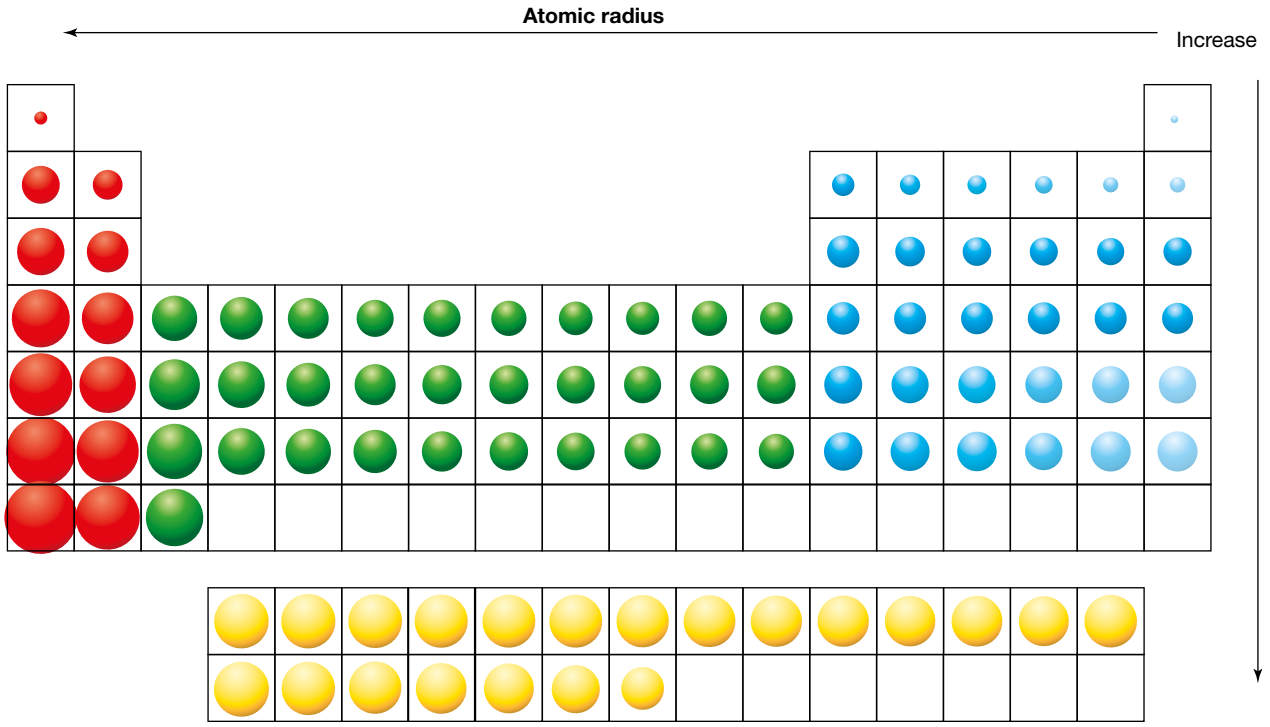

FIGURE 4.13 Atomic size or radius increases down a group and decreases across a period.

Figure 4.13 shows the differences in atomic size of various atoms and the trends in these differences.

As you move down a group, more electrons, protons and neutrons are present. The electrons are positioned in electron shells. Elements in the same period have the same number of electron shells. As you move down a group, the number of shells increases and, thus, so too does the atomic radius.

As you move across a period, the number of electrons and protons increases. The number of shells remains the same. The increase of negatively charged electrons and positively charged protons across the group means a stronger attraction exists between the shell and the nucleus, causing the atomic radius to decrease.

on Resources

eWorkbook	Trends in the periodic table (ewbk-5009)
Video eLesson	Malleability (eles-2033)
Interactivity	Periodic table (int-0758)
assess on	Additional automatically marked question sets

4.2 Exercise

learnON

To answer questions online and to receive **immediate feedback** and **sample responses** for every question, go to your learnON title at www.jacplus.com.au.

Select your pathway

LEVEL 1	LEVEL 2	LEVEL 3
Questions	Questions	Questions
1, 2, 3, 7	4, 5, 9, 10, 11	6, 8, 12, 13

Remember and understand

1. State whether the following statements are true or false.
   a. The noble gases are found in group 18.
   b. The non-metals are found in the upper right-hand side of the periodic table.
   c. There are more non-metals than metals.
   d. All the elements that are found naturally as liquids are metals.
2. What is the name of the element in the following?
   a. Group 2, period 3
   b. Group 17, period 2
   c. Group 1, period 4
   d. Group 18, period 3
3. Copy or print a blank periodic table. (A blank periodic table is available to download in the digital documents.)
   Label where you would find the following elements: the noble gases, the alkali metals, the alkaline earth metals, the halogens and the transition metals.
4.

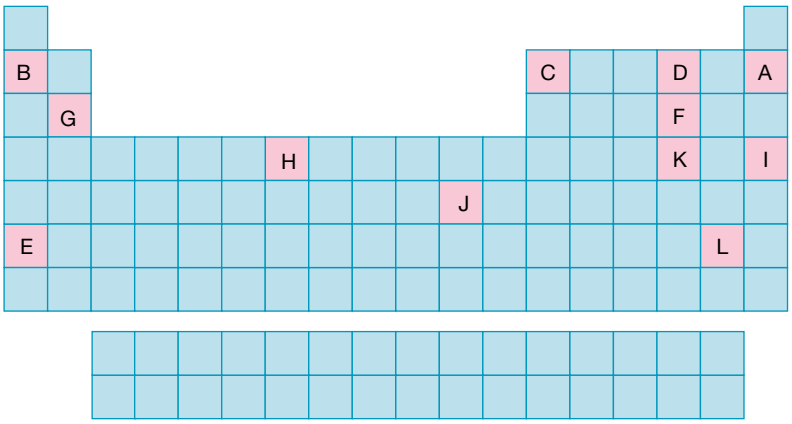

In the outline of the periodic table shown, some of the elements have been replaced by letters. Using the correct chemical symbols, write down which of these elements fit the following categories.

   a. Two elements that are gases at room temperature
   b. Two elements that are metals
   c. Two elements that are transition elements
   d. Two elements that are noble gases
   e. Two elements that are in the same group
   f. Two elements that are in the same period
   g. The elements that are alkali metals
   h. The element that is a halogen
5. At room temperature, which group of the periodic table consists exclusively of gases?

Apply and analyse

6. Explain why the relative atomic mass of an element is often different from the mass number for an individual atom of that element.
7. Describe what happens to the metallic character of the elements as you go across the periodic table (from left to right).
8. SIS Explain how Mendeleev was able to predict the properties of elements even before they were discovered.

9. Complete the following table containing atoms of various elements.

Nuclide symbol	Name	Atomic number	Mass number	Number of protons	Number of neutrons	Number of electrons
a. $^{7}_{3}Li$						
b.		30	65			
c.				18	22	
d.			197			79
e.	Uranium		238			

10.

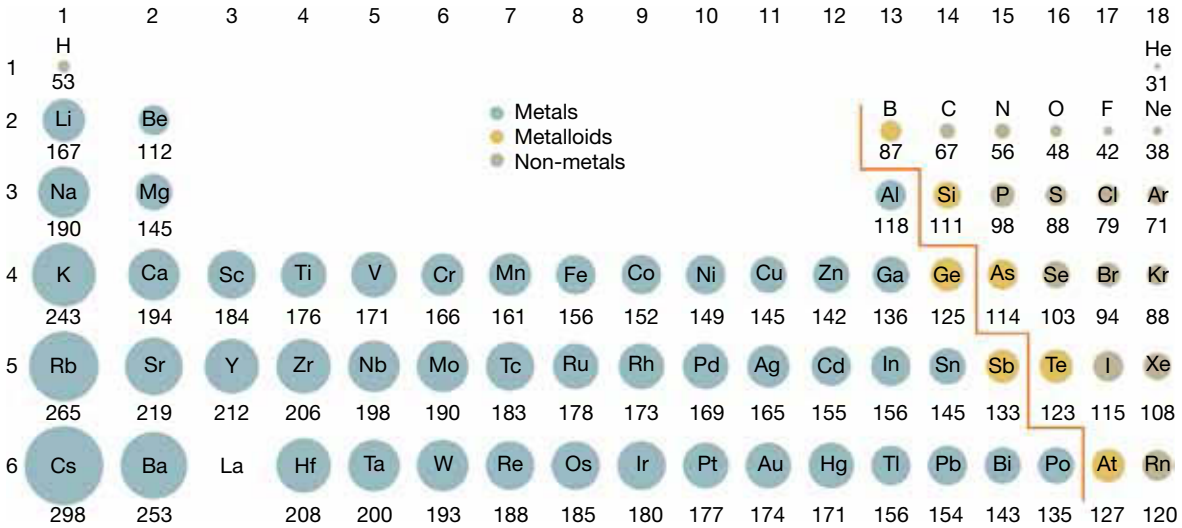

SIS The diagram provided shows atomic radius (size) across the periodic table.

a. Identify the trend across a period.
b. Which sub-atomic particles are furthest from the nucleus, and affect the atomic radius?
c. Which sub-atomic particles attract your answer to part (b)?
d. What happens to the number of protons across a period? Explain how this links to atomic radius.

Evaluate and create

11. SIS You have been asked to determine if an element is a metal or a non-metal based on some qualitative data.

TABLE Properties of an unknown element

Test	Observation
State at room temperature	Solid
Electrical conductivity	No

a. Referring to the data, state whether this is a metal or a non-metal. Explain your response.
b. Identify the element using the additional information provided in the following table. Explain your answer referring to the characteristics in the table.

TABLE Information and characteristics for the unknown element

Characteristic	Information
Group	In the same group as tellurium
Reactivity	More reactive than selenium

12. Find out which single element makes up about three-quarters of the mass of the universe. Write a summary report outlining properties of this element.

13. SIS It is said that the stars are the 'element factories of the universe'; that is, stars make the elements. Do some research and report on how the stars make elements.

Fully worked solutions and sample responses are available in your digital formats.

4.3 Electrons, electron configuration and shells

LEARNING INTENTION

At the end of this subtopic you will be able to describe how electrons exist in energy levels around the nucleus called shells.

4.3.1 The influence of electrons

Chemical reactions are fundamentally about electrons moving around, leading to atoms being joined or bonded together. The electrons in each atom account for the chemical behaviour of all matter, because they form the outermost part of the atom.

Shells of electrons

Drawing an accurate picture of an atom using a diagram is difficult because electrons cannot be observed like most particles. Their exact location within the atom is never known — they tend to behave like a 'cloud' of negative charge (see figure 4.14).

An **electron shell diagram** is a simplified model of an atom (see figure 4.15)

- The nucleus of the atom, containing protons and neutrons, is drawn in the middle.
- Electrons are arranged in a series of energy levels around the nucleus.

These energy levels are called **shells** and are drawn as concentric rings around the nucleus. The electrons in the inner shells are more strongly attracted to the nucleus than those in the outer shells.

electron shell diagram a diagram showing electrons in their shells around the nucleus of an atom

shells energy levels surrounding the nucleus of an atom into which electrons are arranged

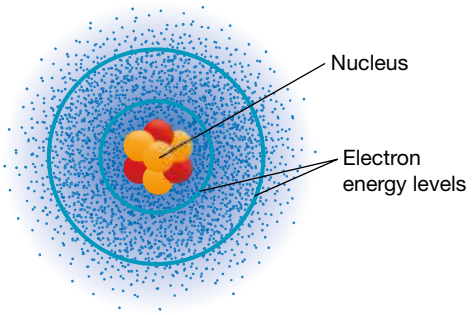

FIGURE 4.14 An atom containing a cloud of electrons arranged into energy levels or shells.

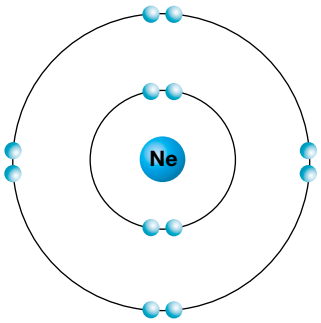

FIGURE 4.15 An electron shell diagram

SCIENCE INQUIRY SKILLS: Using diagrams

Scientists use diagrams rather than drawings to represent models and processes. Diagrams allow important information to be conveyed in a simple and clear manner and are much easier to create than complex drawings.

Shells can be thought of like a series of 'drawers' that act to store electrons. Each additional shell is further from the nucleus and larger, so can accommodate more electrons.

For example:

- The fourth shell holds a maximum of 2×4^2 electrons, which is 32 electrons.
- The fifth shell holds a maximum of 2×5^2 electrons, which is 50 electrons.

TABLE 4.3 The different electrons per shell

Shell	Number of electrons
1	2
2	8
3	16
4	32
n	$2n^2$

The maximum number of electrons in each shell can be calculated using the rule: the nth shell holds a maximum of $2n^2$ electrons.

Electron configuration

The **electron configuration** of an element is an ordered list of the number of electrons in each shell.

TABLE 4.4 Different electron configurations of four elements

Element	Electron configuration
Lithium	2,1
Silicon	2,8,4
Magnesium	2,8,2
Phosphorus	2,8,5

Determining electron configuration

To determine the electron configuration (for elements with an atomic number up to 18), the following steps should be followed.

1. Identify the number of electrons in the particle. For an atom, this is the same as the atomic number (the number of protons).
2. Add electrons to shell 1 until it is full (two electrons).
3. Add any remaining electrons to shell 2 until it is full (eight electrons).
4. Continue adding the electrons until all electrons are assigned to a shell.
5. Write the list of electrons in each shell separated by commas.

The following steps show how this can be applied to a sodium atom.

1. Sodium has an atomic number of 11 so has 11 protons and 11 electrons.
2. Add two electrons to shell 1 so it is full. This leaves $11 - 2 = 9$ electrons remaining.
3. Add eight electrons to shell 2. This leaves $9 - 8 = 1$ electron remaining.
4. Add the last electron to shell 3.
5. The electron configuration is 2,8,1.

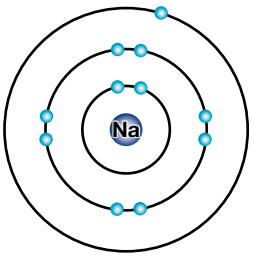

FIGURE 4.16 An electron shell diagram of a sodium atom

DISCUSSION

Electrons and protons have opposite charges so are electrostatically attracted. This poses a question: why don't the electrons spiral into the nucleus?

electron configuration an ordered list of the number of electrons in each electron shell, from inner (low energy) to outer (higher energy) shells

4.3.2 The periodic table explained

When Mendeleev and Meyer grouped elements on the basis of their similar chemical properties, they were not aware of the existence of electrons. We can now explain many of their observations using our understanding of electron shells.

In subtopic 4.2, trends in the periodic table were introduced. The patterns of electron configuration down groups and across periods substantially contribute to these trends.

int-5798

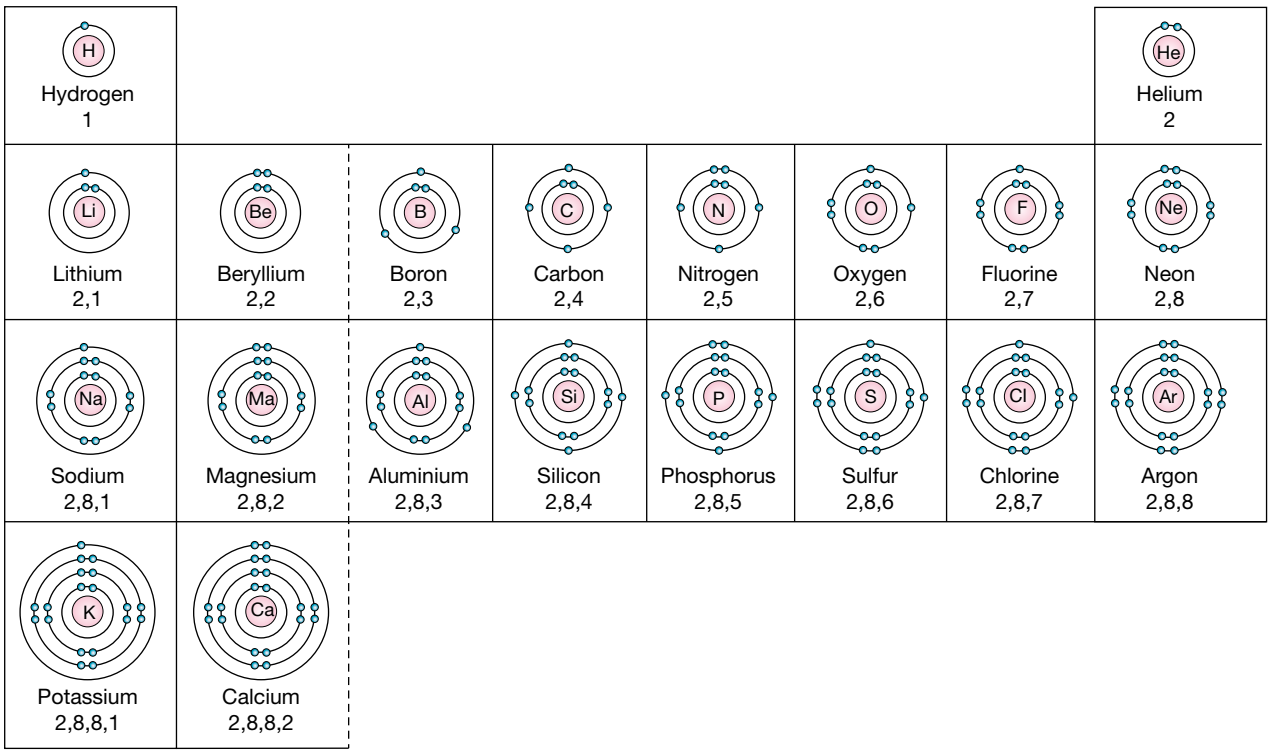

FIGURE 4.17 Patterns of electron configuration in the periodic table.

- **Periods (rows):** Moving down a group from one period to the next adds an electron shell.
- **Groups (columns):** Moving across a period from left to right increases the number of outer shell electrons.

The electrons in the outer shell are called **valence electrons** and are important because they are involved in chemical reactions. Atoms in the same group have the same number of valence electrons; therefore, they have similar chemical properties. (In the first 20 elements, helium is an exception to this, but it has a full outer shell like all other elements in its group.) No more than eight valence electrons can be present, regardless of what shell is the outermost shell. If more than eight valence electrons are present, the atom becomes unstable.

Filling up in turn

The periodic table contains a great deal of information about electron configuration.

- The first shell can hold up to two electrons, so there are two elements in the first period, with hydrogen containing one electron and helium containing two.
- The second shell holds up to eight electrons, so there are eight elements in the second period.
- The third shell is a bit more complicated, as there are eight elements in the period, even though shell 3 can hold 18 electrons. Let's look at a worked example in table 4.5 to explain this shell.

valence electrons outer shell electrons involved in chemical reactions

TABLE 4.5 Worked example of the potassium atom

Principle	Potassium example
The outer shell of an atom can never hold more than eight electrons as the atom would then become unstable.	Electron configuration 2,8,9 Shell 3 has nine electrons so this would be unstable.
Before the third shell is yet to be filled completely, electrons begin to fill the fourth shell.	Electron configuration 2,8,8,1

This stabilises the atoms because the third shell is no longer the outer shell. The filling of the third shell resumes in the block of elements from scandium to zinc (the transition metals). Once the third shell is full, the fourth shell continues to fill from gallium to xenon.

TABLE 4.6 Electron configurations of different elements

Element	Symbol	Atomic number	Electron configuration
Oxygen	O	8	2,6
Fluorine	F	9	2,7
Neon	Ne	10	2,8
Sodium	Na	11	2,8,1
Magnesium	Mg	12	2,8,2
Sulfur	S	16	2,8,6
Chlorine	Cl	17	2,8,7
Argon	Ar	18	2,8,8
Potassium	K	19	2,8,8,1
Calcium	C	20	2,8,8,2

Note that the fourth shell of the potassium and the calcium atom begins filling before the third shell is full.

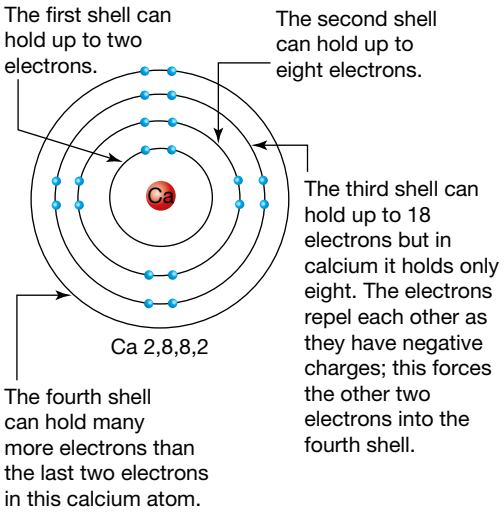

FIGURE 4.18 A calcium atom has 20 electrons.

SCIENCE AS A HUMAN ENDEAVOUR: Quantum mechanics

Quantum mechanics is the branch of science which focuses on the sub-atomic level, including the behaviour of electrons and shells. It is a famously complicated field, which led the Nobel Laureate in physics, Richard Feynman, to state, 'If you think you understand quantum mechanics, then you don't understand quantum mechanics'.

on Resources

eWorkbooks Electron shells (ewbk-5011)
Electron configuration (ewbk-5013)

Interactivity Shell-shocked (int-0676)

4.3.3 Upwardly mobile electrons

Shells are stable energy levels for electrons, although if enough energy is supplied to an atom, electrons can move from one shell (or energy level) to another (higher) energy level.

A simple experiment called a **flame test** can be used to demonstrate this process.

1. Heat a substance in a flame.
2. Heat energy is absorbed by electrons in the atom, exciting it from the **ground state** to a higher energy level.
3. When the substance cools, electrons fall down in energy levels and the atom changes from the **excited state** to the ground state.
4. When electrons fall back down, they release light energy, which may be visible as colours.

The size of the difference in energy levels determines the colour of the light. Energy levels are slightly different distances apart in different atoms, so flame colours can be used to identify elements.

flame test a type of test in which an element is heated so the atom moves from a ground state to an excited state, and releases coloured light as the electrons fall back down

ground state the lowest energy state of an atom

excited state the highest energy state of an atom, in which electrons jump to a higher shell

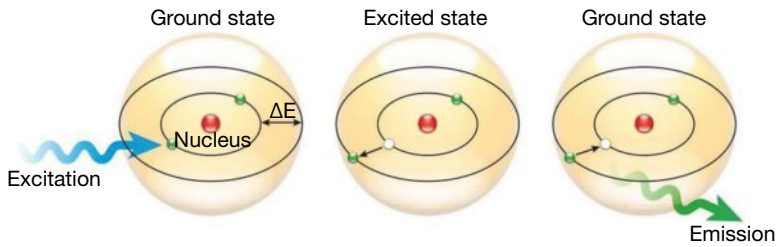

FIGURE 4.19 Electrons can absorb energy to move to a higher energy level and emit energy when they fall back to a lower energy level.

eles-2712

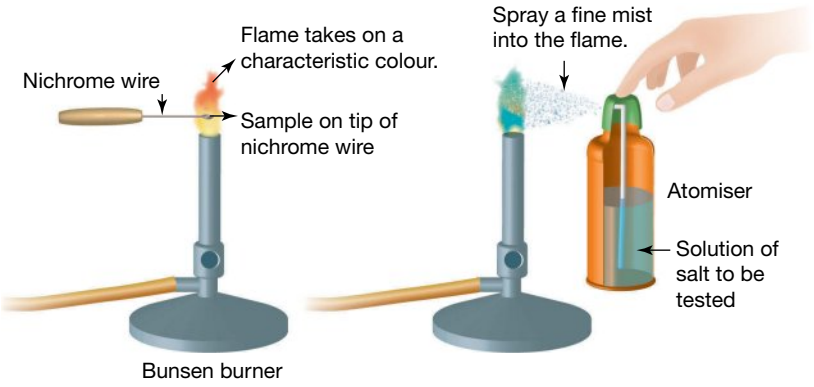

FIGURE 4.21 Various metal ions produce characteristic colours when they are volatilised in a flame.

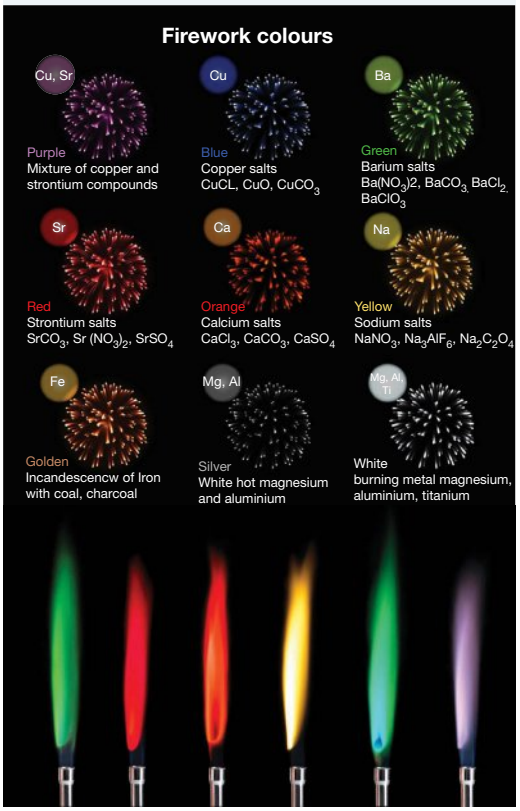

FIGURE 4.20 Fireworks use the principles of the flame test to produce many colours.

elog-0604

INVESTIGATION 4.4

Flame tests

Aim

To observe evidence of electrons dropping from one energy level to another

Materials

- safety glasses and laboratory coat
- 2 mol L^{-1} hydrochloric acid
- Bunsen burner, heatproof mat and matches
- 5 evaporating dishes
- barium carbonate
- sodium carbonate
- copper carbonate
- potassium carbonate
- strontium carbonate
- 10 mL measuring cylinder
- spatula

CAUTION

Laboratory coats and safety glasses must be worn at all times.

Method

1. Place 10 mL of 2 mol L^{-1} hydrochloric acid in an evaporating dish and place the dish on a heatproof mat.
2. Add a spatula full of the barium carbonate to the evaporating dish.
3.

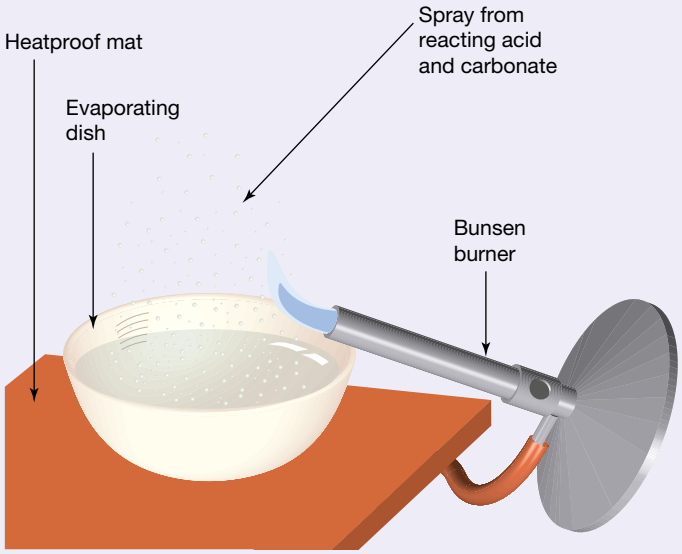

Carefully hold the lit Bunsen burner at an angle over the spray produced by the reacting acid and carbonate as shown in the figure provided. Observe the change in the colour of the flame.
4. Repeat using the other carbonates. Use a different evaporating dish each time.

Note: this is one method of performing flame tests. Other methods involve using nichrome wires and dipping these into the hydrochloric acid and the element being tested.

Results

Record the colours produced by the different carbonates in a suitable table.

Discussion

1. Identify the independent (tested), dependent (measured) and controlled (constant) variables in this investigation.
2. Why is it important to only explore one IV at a time?
3. What is the purpose of controlling variables in this investigation?
4. Flame tests provide evidence that electrons do actually occupy different energy levels. Why do different elements produce different colours?
5. Is it the metal part of the compound or the carbonate part (carbon and oxygen) that produces the colour? How do you know?

Conclusion

Write a clear conclusion, summarising the key findings of your investigation, with reference to the aim.

on Resources

assess on Additional automatically marked question sets

4.3 Exercise

learnON

To answer questions online and to receive **immediate feedback** and **sample responses** for every question, go to your learnON title at www.jacplus.com.au.

Select your pathway

LEVEL 1	LEVEL 2	LEVEL 3
Questions 1, 3, 4, 5	Questions 2, 6, 7, 9	Questions 8, 10, 11

Remember and understand

1. What is the name given to the different energy levels in which electrons can be found?
2. How many electrons are needed to fill the following?
   a. The first shell b. The second shell c. The third shell d. The fourth shell
3. MC What element has the electron configuration 2,8,3?
   A. Aluminium B. Boron C. Sodium D. Silicon
4. What information about the electron configuration is given by the group number of an element?
5. What information about the electron configuration is given by the period number of an element?

Apply and analyse

6. Complete the following table of atoms using your periodic table.

TABLE The electron configurations of different elements

Element name	Atomic number	Number of electrons	Electron configuration
a. Carbon			
b.	15		
c.			2
d.			2,8,8,1
e.		5	
f. Neon			
g. Calcium			
h.		14	

7. a. If an atom of an element has one electron in its outer shell, is it a metal or a non-metal? Explain your answer.
   b. If an atom of an element has seven electrons in its outer shell, is it a metal or a non-metal? Explain your answer.
   c. What is special about elements that have eight electrons in their outer shell?
8. Describe the maximum number of electron shells in the known elements. What is its maximum number of electrons?

Evaluate and create

9. SIS A student is provided with samples of two elements and asked to identify them. The samples are labelled A and B.
   a. The student performs a series of flame tests for known substances on sample A and records the data in the table. Additionally, they are told that atoms of element A have two valence electrons. Identify the element and explain your answer.
   b. Explain whether the data in the table is quantitative or qualitative.
   c. The student is told that a cold sample of element B absorbs orange light energy. Do you think this observation can be used to identify the element based on the flame test data in the table provided? If so, identify the sample B and explain your answer.

TABLE Flame test results

Sample	Colour
A	Green
Sodium	Yellow
Strontium	Red
Potassium	Purple
Calcium	Orange
Barium	Green
Boron	Green

10. SIS Identify an experimental technique which demonstrates the existence of electron shells and explain the observations which lead to this conclusion.
11. Currently, the element with the atomic number 120 has not officially been discovered and remains hypothetical. Research this element and summarise some of its likely properties. Note down the likely electron configuration for an atom of this element.

Fully worked solutions and sample responses are available in your digital formats.

4.4 Ionic bonding — Give and take

LEARNING INTENTION

At the end of this subtopic you will be able to describe ionic bonding in terms of the formation of ions and relate it to the number of electrons in the outer electron shells of atoms.

4.4.1 It's the shell structure that counts

Knowledge of the electron shell structures of atoms helps us to understand how compounds such as sodium chloride (table salt) form. When atoms react with each other to form compounds, it is the electrons in the outer shell that are important in determining the type of reaction that occurs.

Two examples of bonds forming between atoms are:
- ionic bonds which form between metals and non-metals
- covalent bonds which form between non-metals.

It's great to be noble

In 1919, Irving Langmuir suggested that the noble gases do not react to form compounds because they have a stable electron configuration of eight electrons in their outer shell. Most other atoms react because their electron arrangements are less stable than those of the noble gases. Atoms become more stable when they attain an electron arrangement that is the same as that of the noble gases. Chemical reactions can allow atoms to obtain this arrangement.

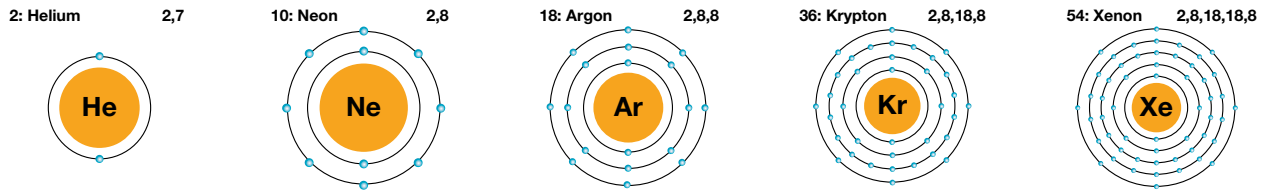

FIGURE 4.22 The full outer shells of the noble gases

The tendency of atoms to gain or lose electrons in order to have eight in their outer shell is known as the **octet rule**. For elements that only contain electrons in shell 1 this is termed the **duet rule**, because shell 1 can only contain a maximum of two electrons.

The atoms of other elements must gain or lose electrons to attain full outer shells. In this way they become more stable, ending up with the electron arrangement of the nearest noble gas in the periodic table. We can predict how many electrons will be gained or lost by an atom using the periodic table, as highlighted in section 4.4.2

octet rule the tendency of atoms to gain or lose electrons to have eight in their outer shell

duet rule the tendency of elements that only contain electrons in shell 1 to gain electrons to have two

DISCUSSION

Unstable things transforming into more stable things is a fundamental concept in chemistry. The octet rule tells us which particles are more stable than others and allows us to predict changes which could occur to increase stability. Such processes are frequently chemical reactions.

Do you think there are more unstable or stable substances present in the world? Why do you think that is the case?

4.4.2 Some gain, some lose

Atoms that have lost or gained electrons and therefore carry an electric charge are called **ions**. The charge on an ion for any element can be deduced by identifying the number of valence electrons, using the group number from the periodic table.

Metal atoms, such as sodium, magnesium and potassium, have a small number of outer shell electrons.

- They form ions by losing the few electrons in their outer shell. The next shell becomes the outer shell and contains 8 electrons.
- This means that metal ions have more protons than electrons and so are positively charged.
- For example, the magnesium atom loses its two outer shell electrons to become a positively charged magnesium ion. The symbol for the magnesium ion is Mg^{2+}. The '2+' means that two electrons have been lost to form the ion.
- Positively charged ions are called **cations**.

Non-metal atoms form ions by gaining electrons to fill their outer shell.

- These ions contain more electrons than protons, so they are negatively charged.
- For example, the chlorine atom gains one electron to fill its outer shell, becoming a negatively charged chloride ion. Its symbol is Cl^-. The '–' means that one electron has been gained to form the ion.
- Negatively charged ions are called **anions**.

Figure 4.23 shows how sodium and chlorine atoms lose and gain electrons respectively to form ions.

- The sodium atom loses an electron from shell 3, so that shell 2 is the outer shell of the sodium ion.
- Note that the sodium atom becomes a sodium ion and that the chlorine atom becomes a chlo*ride* ion. When non-metals form ions, the suffix '-ide' is used.

ions atoms that have lost or gained electrons and carry an electrical charge

cations atoms that have lost electrons to become positively charged ions

anions atoms that have gained electrons to become negatively charged ions

TABLE 4.7 A summary of metals and non-metals in ionic bonding

Metal or non-metal	Gain or lose valence electrons	Charge on ion	Name of ion	Example	Name of ion
Metal	Lose	Positive	Cation	Mg^{2+}	Magnesium
Non-metal	Gain	Negative	Anion	Cl^-	Chloride

int-5799

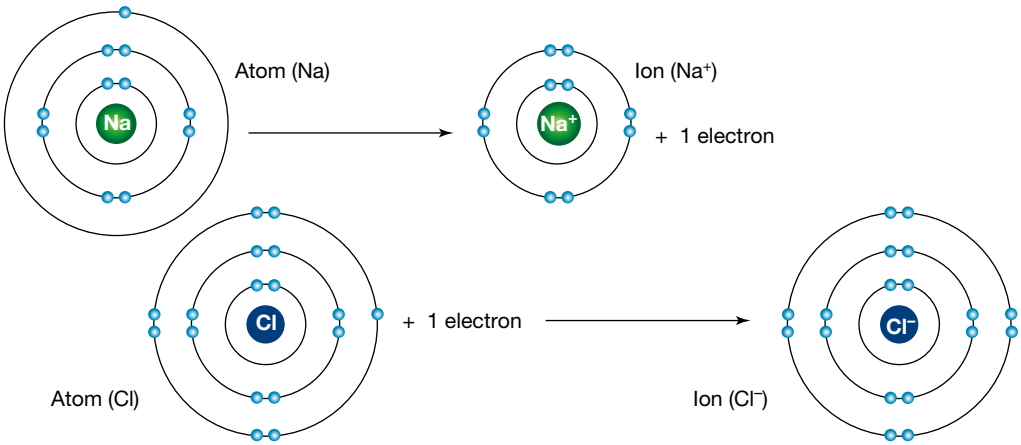

FIGURE 4.23 How sodium and chlorine atoms form ions

Determining the charge of an ion

1. The last numeral in the group number indicates the number of valence electrons; for example, group 1 has one valence electron and group 17 has seven valence electrons.
2. Determine how many electrons are lost by a metal atom or gained by a non-metal atom to have a full outer shell.
3. Determine the charge on the ion and write the symbol.

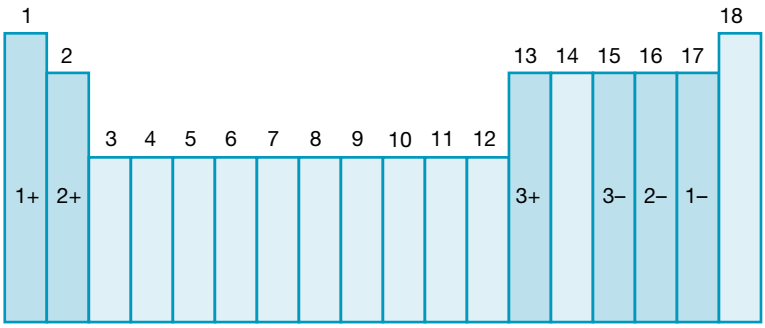

FIGURE 4.24 The periodic table can be used to determine the charge on an ion. Group 14 can vary with the ion it forms. Note that the 1 in the 1+ and 1– is often not written (instead the charges are referred to as + and – respectively).

TABLE 4.8 Using the group number to determine the charge on a metal ion

Group	Elements	Atomic electron configuration	Number of valence electrons	Electrons lost to form full outer shell	Symbol of ion
1	Li	2,1	1	1	Li^+
	Na	2,8,1	1	1	Na^+
2	Be	2,2	2	2	Be^{2+}
	Mg	2,8,2	2	2	Mg^{2+}
13	Al	2,8,3	3	3	Al^{3+}

TABLE 4.9 Using the group number to determine the charge on a non-metal ion

Group	Elements	Atomic electron configuration	Number of valence electrons	Electrons gained to form full outer shell	Symbol of ion
15	N	2,5	5	3	N^{3-}
	P	2,8,5	5	3	P^{3-}
16	O	2,6	6	2	O^{2-}
	S	2,8,6	6	2	S^{2-}
17	F	2,7	7	1	F^{-}
	Cl	2,8,7	7	1	Cl^{-}

Elements in group 14 (such as carbon, lead and tin) are in a unique situation. Do they gain four or lose four? Some of these, such as carbon, tend to do neither and do not usually participate in ionic bonding (instead undergoing covalent bonding). Others, such as lead and tin, being metals, can lose their outershell electrons and form positive ions.

4.4.3 It's a game of give and take

Chemical bonding between ions is the process of particles 'sticking together' and is always due to **electrostatic attraction** between oppositely charged particles. When cations and anions are close to each other they undergo electrostatic attraction forming an **ionic bond** and a new **ionic compound**.

Ionic bonds most commonly form between metal cations and non-metal anions. In the sodium chloride example:

1. an electron is transferred from a sodium atom to a chlorine atom forming two ions
2. an ionic bond forms between the ions.

It is the second step that is the formation of an ionic bond; however, the electron transfer in the first step will be the focus of this section.

Electron transfer diagrams are a useful way to show the movement of electrons from metal to non-metal atom(s).

1. Draw diagrams of the reactant atoms with electrons arranged in shells. *Note:* it is customary to draw electrons as pairs, as shown in figure 4.25.
2. Draw an arrow to show the movement of an electron from a metal atom to a non-metal atom.

int-5800

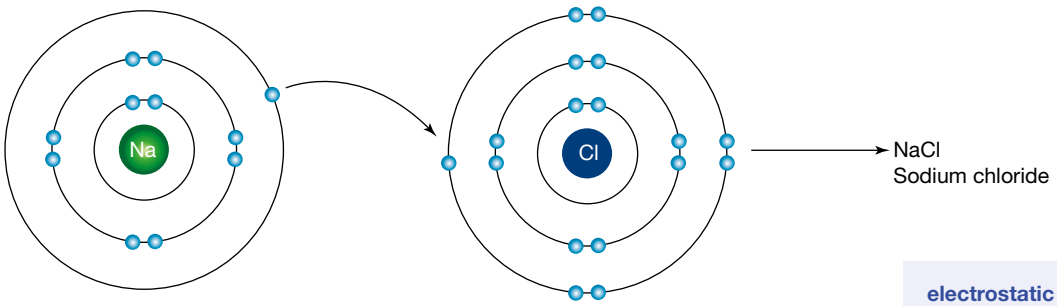

FIGURE 4.25 Electron transfer diagram for the formation of sodium chloride

In many situations, more than two atoms may be involved to ensure that all the elements achieve eight electrons in their outer shell, as shown in figure 4.26. For example, when magnesium reacts with chlorine to form magnesium chloride, each magnesium atom loses two electrons. Since each chlorine atom needs to gain only one electron, a magnesium atom gives one electron to each of two chlorine atoms. The resulting Mg^{2+} and Cl^{-} ions are attracted to each other to form the compound $MgCl_2$.

electrostatic attraction the attraction between two oppositely charged bodies

ionic bond an attractive force between ions with opposite electrical charge

ionic compounds compounds containing positive and negative ions held together by the electrostatic force

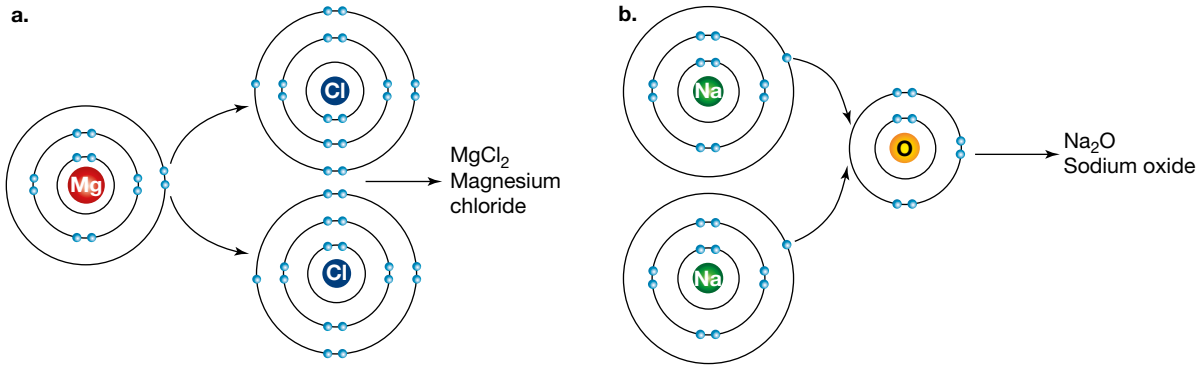

FIGURE 4.26 Electron transfer diagram involving more than two atoms. **a.** Magnesium chloride involves the two chlorine atoms each receiving an electron from magnesium, to form stable chloride ions. **b.** Sodium oxide involves two sodium atoms each giving their electron to oxygen, allowing it to form the stable oxide ion.

When an ionic compound forms, the naming of this is based on the ions it contains. The metal, which loses electrons to form a cation, retains its name, forming the first word of the ionic compound. The non-metal, which loses electrons to form an anion, changes its name to end in -ide, forming the second half of the name of the ionic compound.

TABLE 4.10 Different cations and anions and their ion names

Cations (positive ions)			Anions (negative ions)		
Atom name	**Ion name**	**Chemical symbol**	**Atom name**	**Ion name**	**Chemical symbol**
lithium	lithium	Li^+	iodine	iodide	I^-
sodium	sodium	Na^+	fluorine	fluoride	F^-
potassium	potassium	K^+	chlorine	chloride	Cl^-
calcium	calcium	Ca^{2+}	oxygen	oxide	O^{2-}
aluminium	aluminium	Al^{3+}	nitrogen	nitride	N^{3-}

4.4.4 What do ionic compounds have in common?

Ionic compounds contain many cations and anions bonded together in a large structure called a **lattice** (see figure 4.27). Within lattices, the cations and anions alternate in three dimensions. They are also present in equal numbers so the overall charge in neutral. When we look at an ionic lattice, we see a crystal structure.

lattice a structure in which particles are bonded to each other to form crystal structures

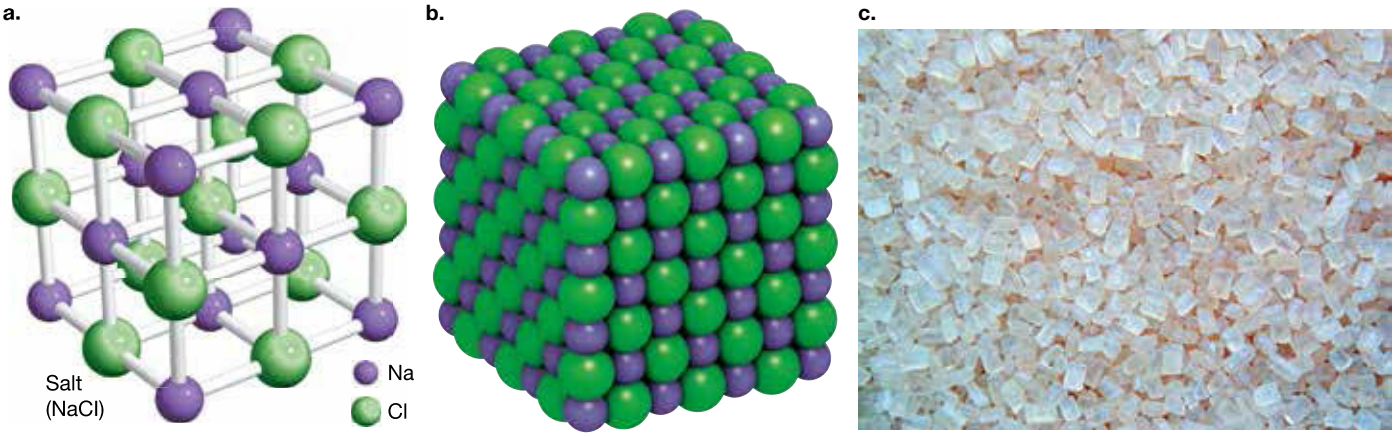

FIGURE 4.27 **a.** A stick and ball representation of the lattice structure of sodium chloride; the sticks represent the bonds between the atoms. **b.** The ions in the lattice are effectively held in a tight arrangement. **c.** Individual salt crystals form regular square blocks because of the ionic lattice.

Ionic compounds have the following properties due to the strong ionic bonds and the lattice structure.

- They are usually solids at room temperature.
- They normally have very high melting points because the electrostatic force of attraction between the ions is very strong.
- They are brittle as when a force is applied to the lattice the ions with like charges align and actively repel each other, shattering the lattice.
- They usually dissolve in water to form **aqueous solutions**. (The word aqueous comes from the Latin word *aqua*, meaning 'water'. Other words beginning with the prefixes aque- or aqua- relate to water; for example, aqueduct, aquatic, aqualung).
- Their aqueous solutions normally conduct electricity.

aqueous solutions solutions in which water is the solvent

on Resources

eWorkbook	Ionic bonding (ewbk-5015)
Interactivities	Pass the salt (int-0675) Ionic models (int-6351)
assessON	Additional automatically marked question sets

4.4 Exercise

learnON

To answer questions online and to receive **immediate feedback** and **sample responses** for every question, go to your learnON title at www.jacplus.com.au.

Select your pathway

LEVEL 1	LEVEL 2	LEVEL 3
Questions	Questions	Questions
2, 3, 5, 7	1, 6, 8, 10	4, 9, 11, 12

Remember and understand

1. Why do ions form?
2. Identify the name used for the following.
   a. A positively charged ion
   b. A negatively charged ion
3. MC Atoms in group 13 are likely to form ions with what charge?
   A. +3 B. –3 C. +1 D. –1
4. Describe three properties of most ionic compounds.
5. What types of elements combine to form ionic compounds?

Apply and analyse

6. Write the symbol for the ion formed by each of the following elements.
   a. Beryllium b. Bromine
7. How many electrons have been gained or lost to form the following ions?
   a. Pb^{4+} b. Br^{-} c. Cr^{3+} d. Se^{2-}

8. a. Copy and complete the following table (you may wish to use a periodic table to assist). The first entry has been completed for you.

TABLE The formation of different ions

Ion symbol	Ion name	Gained electron or lost electrons?	Number of electrons lost/gained	Total number of electrons in ion
a. F^-	Fluoride	Gained	1	10
b.	Sodium			
c.	Nitride			
d.		Lost	3	10

   b. Write the electron configuration of a neon atom.
   c. What do you notice about the electron configuration of all the ions in part (a) and that of a neon atom? Explain your answer.

9. Draw electron transfer diagrams to show how each of the following ionic compounds form.
   a. Lithium chloride
   b. Magnesium fluoride
   c. Aluminium sulfide
   d. Calcium oxide

10. Describe the type of bonding present in a crystal of potassium fluoride, using a clear diagram.

Evaluate and create

11. SIS A student has two metal samples, A and B. They know one is lithium and the other magnesium and have designed an experiment to determine the identify of each sample. The following details and table are listed in their log book.
   1. Burn each metal in oxygen to form a metal oxide
   2. Measure how much oxygen is required to react with the metal
   3. Calculate the ratio of metal ions to oxide ions in the metal oxide

TABLE The ratio of ions in different metal samples

Metal sample	Ratio of metal ions to oxide ions in the metal oxide
A	2 : 1
B	1 : 1

   a. Define the independent variable (IV) and identify the IV for this experiment.
   b. Is the data in the results table quantitative or qualitative data? Justify your answer.
   c. Write the symbol for the following ions.
      i. Lithium
      ii. Magnesium
      iii. Oxide
   d. Identify if sample A is lithium or magnesium. Justify your answer.

12. Research and report on why some transitional metals can form ions of different charges.

Fully worked solutions and sample responses are available in your digital formats.

4.5 Covalent bonding — When sharing works best

LEARNING INTENTION

At the end of this subtopic you will be able to describe covalent bonding in terms of the sharing of electrons in the outer shells of atoms.

4.5.1 Covalent bonding

Ionic compounds form when atoms lose or gain electrons. This process explains how a metal atom can transfer electrons to a non-metal atom. However, it cannot explain how two non-metal atoms each *gain* electrons when bonding.

Atoms can also achieve stable electron configurations by sharing electrons with other atoms to gain a full outer shell. When two or more atoms share electrons, a **covalent bond** is formed. As with all chemical bonding, covalent bonding is the electrostatic attraction between oppositely charged particles, as shown in figure 4.28. In a covalent bond, positive nuclei are attracted to the negative electrons in the bond.

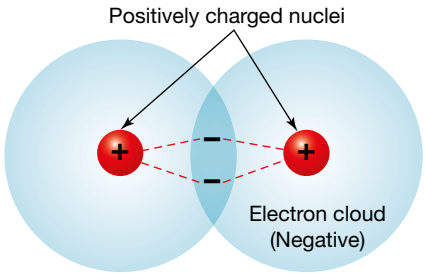

FIGURE 4.28 Electrostatic attraction in a covalent bond

The electrons experience a force of attraction from both nuclei. This negative-positive-negative attraction holds the two particles together

Covalent bonding occurs between non-metal atoms to form **molecules** such as water (H_2O) and carbon dioxide (CO_2), and large **network lattices** such as diamond (C) and quartz (SiO_2).

Molecules can be made of more than one type of atom or made of atoms of the same element. For example, oxygen gas consists of molecules formed when two oxygen atoms share electrons. Water and carbon dioxide are made of different types of atoms.

Network lattices may also be compounds (two or more elements combined) or a single element. The properties of these will be explored in section 4.5.3.

Covalent bonding in water

The octet rule applies to atoms whether they are forming ions and ionic compounds or covalent bonds and molecules (or network lattices).

If we look more closely at a water molecule, we can see that there are covalent bonds between each hydrogen atom and the central oxygen atom, in which electrons between hydrogen and oxygen are shared. In figure 4.29 each hydrogen atom has one valence electron and the oxygen atom has 6. When a covalent bond forms between hydrogen and oxygen, *both* the bonding atoms gain access to the electron, so it contributes to the octet or duet rule.

- Hydrogen started with one valence electron and gained one from the bond for a total of two.
- Oxygen started with six electrons and gained one from each hydrogen atom for a total of eight.

Now both hydrogen and oxygen atoms have stable electron configurations, so water is a stable molecule.

covalent bond a shared pair of electrons holding two atoms together

molecules small particles of a chemical substance consisting of one or more types of atoms

network lattice a lattice in which each atom is covalently bonded to adjacent atoms

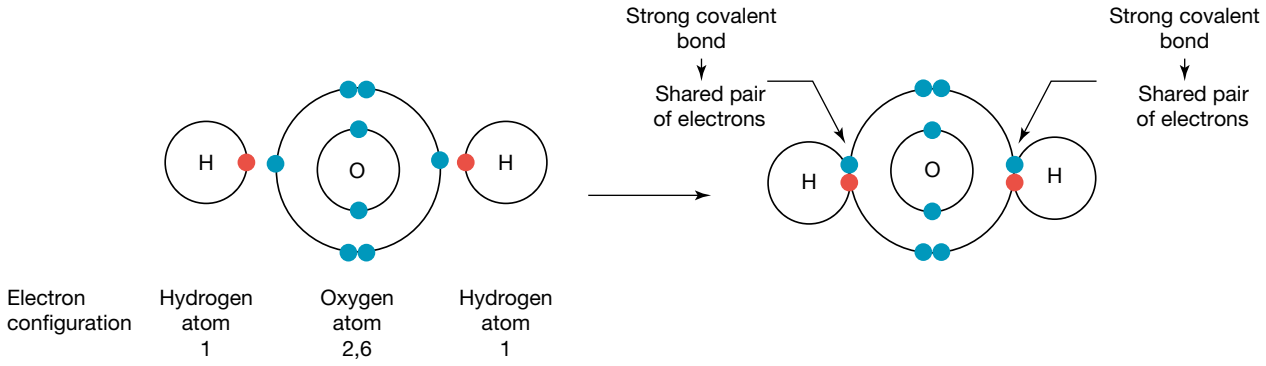

FIGURE 4.29 Formation of covalent bonds between hydrogen and oxygen atoms in a water molecule

4.5.2 Electron dots: what's the point?

To ensure that each atom in a molecule receives the right number of electrons we use **electron dot diagrams** (also known as Lewis structures). Only valence electrons are included in electron dot diagrams as these are the electrons which are involved in bonding and satisfying the octet (or duet) rule.

electron dot diagrams diagrams using dots to represent the electrons in the outer shell of atoms and to show the bonds between atoms in molecules

Drawing electron dot diagrams for an atom

1. Draw the element symbol.
2. Determine the number of outer shell electrons for the atom. (An easy way to do this is to look at the last number of the group.)
3. Add one electron to each of four regions around the symbol until all four regions have an electron or all electrons are assigned.
4. Form pairs with any remaining electrons.

TABLE 4.11 Electron dot diagrams for some elements. Only the valence electrons need to be shown.

Symbol	Electron configuration	Electron dot diagram
H	1	H •
C	2,4	• C • • •
O	2,6	•• • O • • •
F	2,7	•• • F • • •

Using electron dot diagrams for molecules

When elements combine to form **covalent compounds**, they share electrons to achieve a full outer shell with eight electrons (the octet rule). Hydrogen has a full outer shell when it has two electrons (the duet rule), but all the other elements in the table need eight electrons to fill the outer shell.

Drawing electron dot diagrams for a molecule

1. Draw the symbol for the element that will form the most bonds in the centre (the atom that needs the most electrons to gain a full outer shell).
2. Draw the other atoms around (or next to) the central atom.
3. Determine how many valence electrons each atom requires. This will be the number of covalent bonds that it forms.
4. Add a pair of electrons between any two atoms that are forming a covalent bond. These are known as **bonding electrons**.
5. Determine how many electrons each atom has left and add these as **non-bonding pairs** (also known as lone pairs).
6. Check to see that the octet or duet rule is satisfied for all atoms and that all the valence electrons have been drawn.

covalent compounds compounds in which the atoms are held together by covalent bonds

bonding electrons shared electrons holding two atoms together

non-bonding pairs electron pairs not involved in covalent bonding (also known as lone pairs)

structural formula a diagram showing the arrangement of atoms in a substance with covalent bonds drawn as dashes

single covalent bond a covalent bond involving the sharing of one pair of electrons

double covalent bond a covalent bond involving the sharing of two pairs of electrons

triple covalent bond a covalent bond involving the sharing of three pairs of electrons

It is also possible to draw a **structural formula**, where a dash is used to represent bonding electrons. The dash represents the covalent bond and the non-bonding electrons are not drawn.

Not all covalent bonds are the same.

- One pair of electrons forms a **single covalent bond**.
- However, some atoms need to share two pairs of electrons to satisfy the octet rule, forming a **double covalent bond**.
- **Triple covalent bonds** may also be formed when three pairs of electrons are shared between two atoms.

The number of each type of atom required to form a molecule determines the chemical formula for that element (for example, O_2) or compound (for example, H_2O).

TABLE 4.12 The formation of covalent molecules with single covalent bonds

Name and formula	Atoms	Compound	Structural formula	Explanation
Chlorine Cl_2	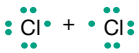	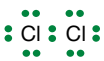	Cl — Cl *Note*: The line represents a sharing of two electrons and is called a single covalent bond.	Each chlorine atom needs to share one electron to gain a full outer shell.
Hydrogen chloride HCl	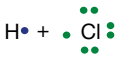	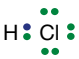	H — Cl	Both the hydrogen and chlorine atom need to share one electron to gain a full outer shell.
Water H_2O	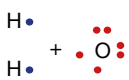	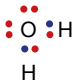	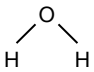	Each hydrogen atom needs one electron and the oxygen atom needs two to gain a full outer shell.

TABLE 4.13 The formation of double and triple covalent bonds

Name and formula	Atoms	Compound	Structural formula	Explanation
Oxygen O_2	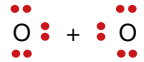	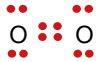	O = O *Note:* the double line represents a double covalent bond.	Each oxygen atom needs to share two electrons to gain a full outer shell.
Nitrogen N_2	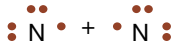	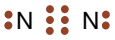	N ≡ N *Note:* the triple line represents a triple covalent bond.	Each nitrogen atom shares three electrons to gain a full outer shell.
Carbon dioxide CO_2	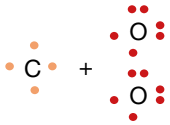	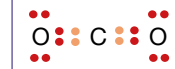	O = C = O	Each oxygen atom needs two electrons and the carbon atom needs four electrons to gain a full outer shell.

DISCUSSION

Antioxidants are chemicals that stop oxygen radicals damaging important molecules, including DNA in our cells. An oxygen radical is a covalent compound containing oxygen that is highly reactive due to containing unpaired electrons. Oxygen radicals are often formed in the body during chemical processes.

Thinking about the valence electrons, why do you think oxygen atoms that occur in our body are so dangerous, yet 21 per cent of the air we breathe to stay alive is molecular oxygen (O_2)?

4.5.3 Properties of covalent compounds

As outlined in section 4.5.1, covalent bonding can lead to the formation of molecules (figure 4.30) and network lattices (figure 4.31). Though these all contain covalent bonding, the properties between them differ.

Most covalent molecules have the following properties.

- They exist as gases, liquids or solids with low melting points because the forces of attraction *between* the molecules are weak.
- They generally do not conduct electricity because they are not made up of ions.

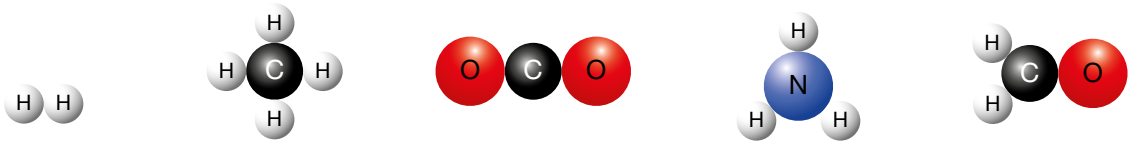

FIGURE 4.30 Different examples of covalent molecules

Hydrogen molecule H_2 | Methane molecule CH_4 | Carbon dioxide molecule CO_2 | Ammonia molecule NH_3 | Formaldehyde molecule CH_2O

Covalent network lattices (such as those shown in figure 4.31) share the following properties.

- They exist as solids due to the high temperatures required to break the strong covalent bonds in the lattice.
- Their other properties are similar to covalent molecules, as listed in preceding list.

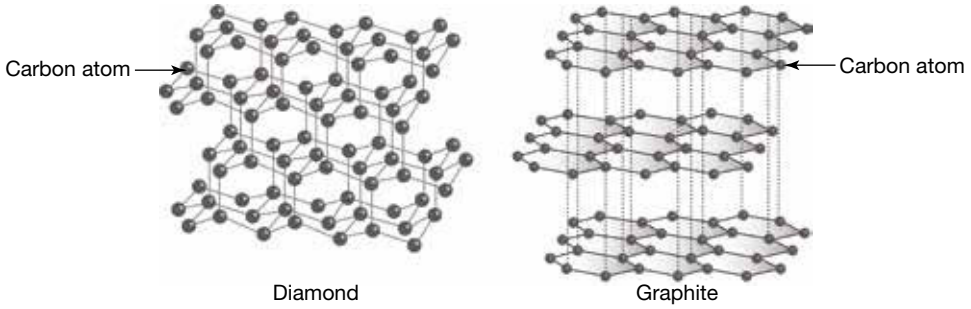

FIGURE 4.31 Different examples of covalent network lattices

on Resources

eWorkbook Covalent molecules (ewbk-5017)

assess on Additional automatically marked question sets

4.5 Exercise

learn on

To answer questions online and to receive **immediate feedback** and **sample responses** for every question, go to your learnON title at www.jacplus.com.au.

Select your pathway

LEVEL 1	LEVEL 2	LEVEL 3
Questions	Questions	Questions
1, 3, 6	2, 5, 7, 11	4, 8, 9, 10

Remember and understand

1. What kinds of elements combine to form covalent compounds?
2. What does an element's electron dot diagram represent?
3. Draw the electron dot diagram for chlorine.
4. Describe two properties of covalent compounds.
5. What is the difference between a single covalent bond and a triple covalent bond in terms of the number of electrons involved?
6. For the covalent compounds shown, state whether their bonds are single, double and/or triple covalent bonds.

a.

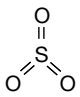

Sulfur trioxide — a gas used to make sulfuric acid

b.

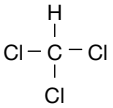

Chloroform — a liquid once used as an anaesthetic

c.

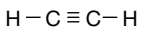

Acetylene — a colourless gas used in welding

Apply and analyse

7. a. Draw electron dot diagrams to show how the following covalent compounds form.
   - i. Hydrogen fluoride (HF)
   - ii. Methane (CH_4)
   - iii. Phosphorus trichloride (PCl_3)
   - iv. Hydrogen sulfide (H_2S)
   - v. Ammonia (NH_3)
   - vi. Carbon disulfide (CS_2)

   b. What pattern emerges between the structural formula of the compound and the number of electrons involved in bonding?

   c. State whether the covalent bonds in the compounds are single, double or triple bonds.

   d. How many pairs of non-bonding electrons does each compound have?

8. Explain why the noble gases don't form covalent compounds. Use diagrams to justify your response.

Evaluate and create

9. SIS Carbon has four valence electrons and chlorine has seven.
   a. Which of these two elements can make the largest variety of different compounds? Explain your answer.
   b. Draw either an electron dot or structural diagram to show the following.
      i. CH_2Cl_2 ii. CCl_4 iii. C_2H_5Cl iv. $C_2H_2Cl_2$ v. C_2HCl
10.

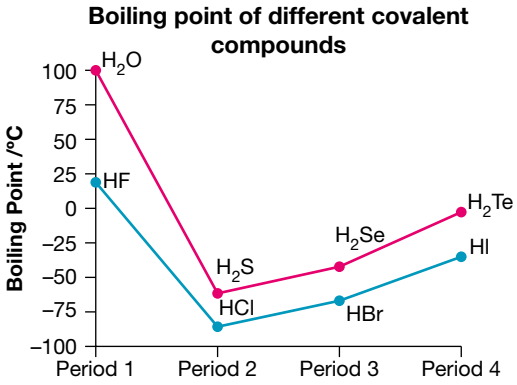

SIS The graph provided shows the boiling points of covalent compounds containing hydrogen.
   a. In addition to hydrogen, each compound contains another element. Which two groups in the periodic table are these elements from?
   b. Which compound has the lowest boiling point?
   c. Do the compounds containing elements from period 2, 3, 4 or 5 have the highest boiling points?
   d. Name all the compounds that will be liquids at room temperature (25 °C).
   e. Which line (pink or blue) includes compounds containing elements from group 16?
   f. Would you predict that H_2Po or HAt would have a higher boiling point? Explain your reasoning.

11. SIS Silicon dioxide, commonly known as silica or sand, is a hard, solid, covalent compound with a very high melting point. Find out about its structure and draw a clear diagram to show this.

Fully worked solutions and sample responses are available in your digital formats.

4.6 The reactivity of metals

LEARNING INTENTION

At the end of this subtopic you will be able to relate the reactivity of metals to the electron shell structure of their atoms and their location in the periodic table.

4.6.1 Reactivity of metals

Have you ever wondered why gold can be found lying near the surface of the Earth and yet we need to mine iron ore and smelt it in large furnaces before we can obtain iron? The answer lies in the reactivity of the metals. Gold is a very unreactive element. It does not combine readily with other elements to form compounds. Most metals are much more reactive than gold.

When the Earth formed, the more reactive metals — including aluminium, copper, zinc and iron — reacted with other elements to form ionic compounds. These compounds are the **mineral ores** from which the metal elements are obtained. Iron ores include haematite (Fe_2O_3), magnetite (Fe_3O_4), siderite ($FeCO_3$), pyrite (FeS_2) and chalcopyrite ($CuFeS_2$).

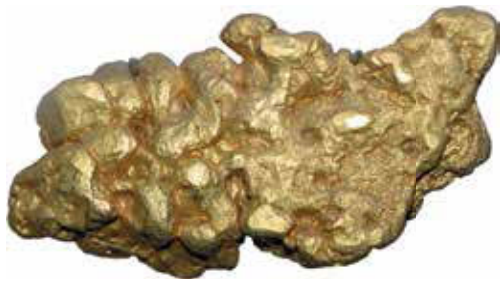

FIGURE 4.32 Few metals are found as elements like gold; most are found as compounds or ores.

mineral ores rocks mined to obtain a metal or other chemical within them

The reactivity of metals is dependent on how easily they are able to give up their outer shell electrons. For example, it is easier for an atom to give up a single electron from an outer shell than to give up two electrons.

The reactivity of metals can be investigated by observing their reactions with acids. A metal reacts with hydrochloric acid according to the equation:

$$\text{metal} + \text{hydrochloric acid} \rightarrow \text{salt} + \text{hydrogen gas}$$

displacement reactions chemical reactions involving the transfer of electrons from the atoms of a more reactive metal to the ions of a less reactive metal

smelting the production of a metal in its molten state

alloy a mixture of several metals or a mixture of a metal and a non-metal

In these reactions between metals and acids, electrons are transferred away from the metal atoms to the hydrogen in the acid, forming positive metal ions and hydrogen gas. The metal is said to have displaced the hydrogen from the acid. For this reason, these reactions are also called **displacement reactions**.

SCIENCE AS A HUMAN ENDEAVOUR: Metals in ancient times

The most powerful ancient civilisations succeeded and prospered because they developed better weapons than their enemies by using metals such as copper, tin and iron. The Mesopotamians, who occupied a large region of the Middle East, learned almost 5000 years ago how to separate copper and tin from their ores using a process called **smelting**.

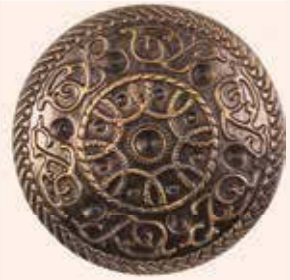

FIGURE 4.33 An ancient bronze shield

Smelting is a chemical process in which carbon reacts with molten ore to separate the relatively pure metal. In ancient times, charcoal was used in furnaces to provide the carbon. They combined molten copper and tin to produce an **alloy** known as bronze, which is resistant to corrosion and harder than both copper and tin. The ancient Egyptians, Persians and Chinese also used bronze in weapons, ornaments, statues and tools.

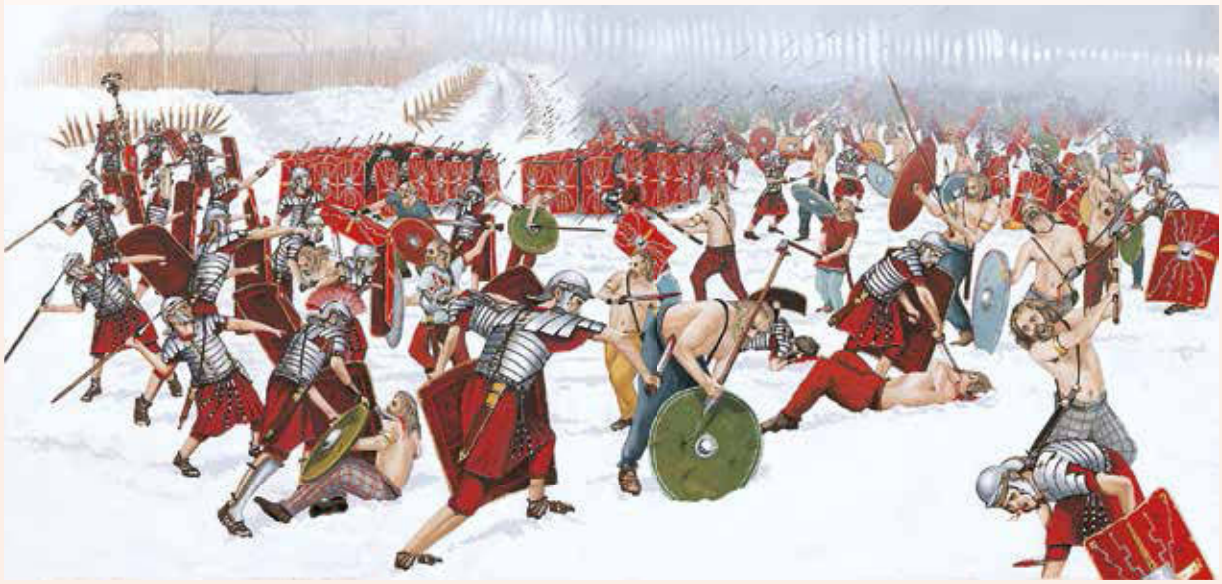

The ancient Romans used the smelting process to separate iron from iron ore. They strengthened it by pounding it with a hammer and used it to produce weapons, shields and armour that was harder and stronger than bronze. The use of iron weapons allowed the Roman legions to rule the Mediterranean world and beyond for over 400 years.

FIGURE 4.34 The gladius (a short iron sword), together with a long iron shield, gave the Roman army a huge advantage over its enemies. The shields were often used by groups of soldiers to form a protective wall and roof known as a *testudo* (tortoise) around themselves.

SCIENCE INQUIRY SKILLS: Evaluating experiments

No experiments are perfectly designed or performed, so scientists always evaluate experiments to consider limitations and the effect of any limitations on the results. This process allows scientists to determine the quality of the results and, therefore, the strength of their conclusions. Sometimes experiments with significant limitations may need to be repeated or even have their method redesigned before they will generate useful data.

A handy method for considering limitations is an evaluation table. In table 4.14 a simple example has been included for the time taken (DV) to boil 50 mL of water using a Bunsen burner.

TABLE 4.14 An example evaluation table

Limitation	Effect on result (DV)	Improvement
A limitation that may affect the result. *Example: Less than 50 mL of water was added as some was left in the measuring device.*	What effect will this limitation have on the result? *Example: Less heat will be required to boil the smaller mass of water, so the time will be lower.*	A simple way to improve either how the method is designed or performed. Where possible, include how this will affect the result (DV). *Example: Use a more accurate method of measuring the water volume (e.g. a pipette) to ensure the correct volume of water is added.*

For most experiments, try to think of two to three limitations and list them in order, starting with the greatest effect on the results and working down to the limitation with the smallest effect.

Note that mistakes such as forgetting to add something or dropping an item of equipment aren't listed as limitations. Under such circumstances the results aren't very useful, so it is much better to repeat the experiment.

elog-0606

INVESTIGATION 4.5

Investigating reactivity

Aim

To investigate the reactivity of a range of metals

Materials

- 5 test tubes and a test-tube rack
- safety glasses, gloves and laboratory coat
- 1 cm × 4 cm piece of magnesium ribbon (or equivalent amount)
- 1 cm × 4 cm piece of zinc, copper, aluminium and iron
- 1 mol L^{-1} hydrochloric acid
- measuring cylinder, small funnel, thermometer and steel wool

CAUTION

Wear safety glasses, gloves and a laboratory coat.

Method

1. Write a clear hypothesis for this investigation, relating to the observations you expect to see.
2. Polish each of the metal pieces with steel wool to remove any coating.
3. Pour 10 mL of acid into each test tube.
4. Measure and record the initial temperature.
5. Add one piece of metal to each test tube. Look for the presence of bubbles on the surface of the metal.
6. Arrange the test tubes in order of increasing bubble production and record your observations.

Results

Record your observations in a suitable table.

- Data should be recorded before, during and after the reaction.
- Describe any changes you observe including but not limited to bubbles, changes in colour of the metal and solution, and any effects on the metal.

Discussion

1. List the metals in order of increasing reactivity.
2. Explain how you know this using evidence from your results.
3. Complete an evaluation table outlining two limitations of this experiment. Use table 4.14 as an example.

TABLE Limitations and improvements for investigating reactivity

Limitation	Effect on result (DV)	Improvement

Conclusion

Summarise your findings from this investigation, linking back to the aim and your hypothesis.

4.6.2 The activity series

The **activity series** (or reactivity series) places the elements in decreasing order of reactivity:

Li → K → Na → Ca → Mg → Al → Mn → Cr → Zn → Fe →
Ni → Sn → Pb → H → Cu → Hg → Ag → Au → Pt.

The activity series can be used to predict how a metal will react with an acid. In order to react with acid and release hydrogen gas, the metal must be *before hydrogen* in the activity series.

- Lithium, potassium, sodium and calcium are the most reactive metals. They are so reactive that they will react with water to produce hydrogen gas.
- Magnesium through to lead will react with acid to form hydrogen gas.
- Copper, mercury and silver will not react with acid to form hydrogen gas.
- Gold and platinum are even less reactive than copper and silver.

DISCUSSION

Most of the elements at the start of the activity series were discovered much later than those at the bottom. Gold, silver, mercury and copper were all discovered over 2000 years ago. Potassium, sodium and calcium were not discovered until 1808. Why do you think this is so?

The activity series and displacement reactions

Let's consider two examples (shown in table 4.15):

- reactions between metals and acids
- reactions between metals and metal salts in solution.

TABLE 4.15 Different reactions involving metals

Reaction	Products	Example
Metal and hydrochloric acid	Hydrogen + metal chloride	$2Na(s) + 2HCl(aq) \rightarrow H_2(g) + 2NaCl(aq)$
Metal A and metal B salt	Metal A salt + metal B	$CuSO_4(aq) + Fe(s) \rightarrow Cu(s) + FeSO_4(aq)$

In the first example in table 4.15, the highly reactive metal atom (Na) loses an electron to form a metal ion (Na^+), which we know is more stable based on the octet rule. The electron is transferred to another atom. In this case, as sodium is more reactive than hydrogen, it displaces the hydrogen atom, which forms hydrogen gas.

activity series a classification of metals in decreasing order of reactivity

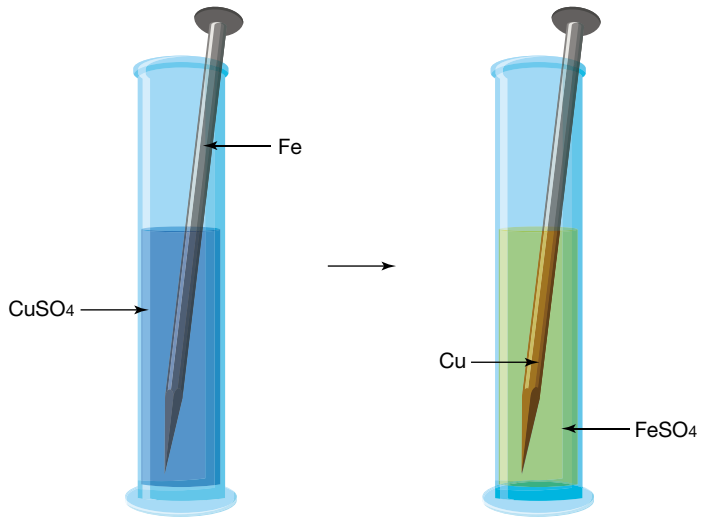

FIGURE 4.35 The displacement reaction involving a metal and metal salt

In the second example in table 4.15, iron (Fe), is more reactive than copper (Cu). Therefore, it is more likely to become an ion and displace the copper. The iron forms a preferential ionic bond with the sulfate over the copper. This reaction can be observed in figure 4.35.

These are often referred to as displacement reactions, which will be explored further in topic 5.

iron + copper sulfate ⟶ copper + iron sulfate

$Fe(s) + CuSO_4(aq) \rightarrow Cu(s) + FeSO_4(aq)$

The activity series and reactivity

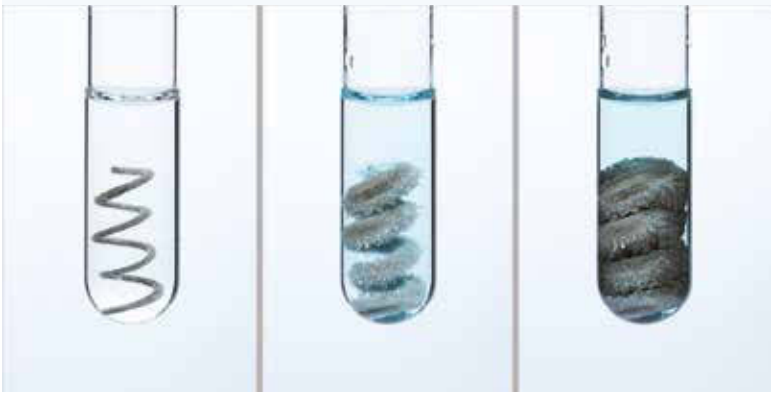

FIGURE 4.36 Production of silver crystals by a displacement reaction between copper atoms and silver ions

The activity series can also be used to compare the reactivity of different metals. When a piece of metal (composed of atoms) is added to a salt solution (containing metal ions) the more reactive metal will form an ion and the less reactive metal will be forced to receive electrons to form an atom. We observe the formation of atoms as metal crystals. This can be seen in figure 4.36, which shows a displacement reaction between copper atoms in the piece of wire and silver ions in the solution occurs. Copper, the more reactive metal, displaces the silver ions.

elog-0608

INVESTIGATION 4.6

Quantified reactivity

Aim

To quantify and measure the reactivity of metals

Materials

- safety glasses, gloves and laboratory coat
- heatproof mat
- steel wool
- gas syringe
- 1 cm × 4 cm piece of zinc, copper, aluminium and iron
- 1 cm × 4 cm piece of magnesium ribbon
- 1 mol L^{-1} hydrochloric acid
- retort stand, bosshead and gas syringe clamp
- 1 cm × 6 cm length of plastic tubing
- 250 mL side-arm conical flask
- rubber stopper to fit conical flask
- stopwatch or clock with second hand
- 50 mL measuring cylinder
- distilled water

Method

1. Polish each of the metal pieces with steel wool to remove any coating.
2.

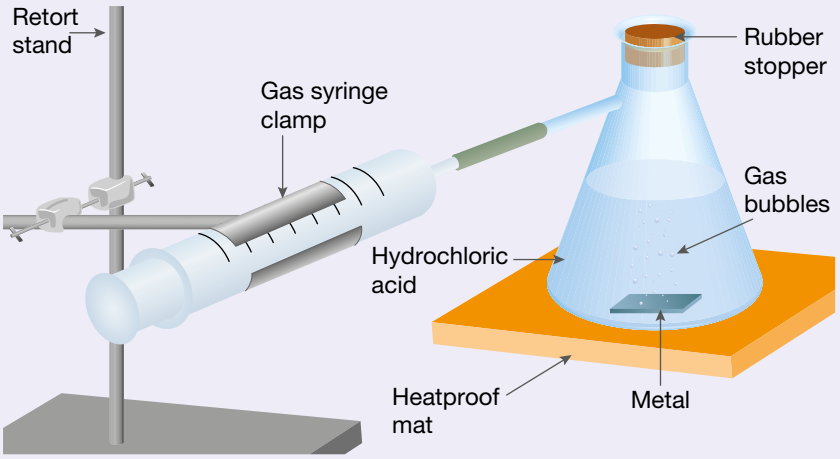

Mount the gas syringe in the clamp as shown in the figure provided. Your teacher will tell you if the syringe needs to be lubricated. Push the plunger fully in and attach the plastic tubing to the nozzle.
3. Pour 50 mL of acid into the flask.
4. Connect the other end of the plastic tubing to the conical flask.
5. Place one of the pieces of metal in the conical flask and quickly seal with the rubber stopper.
6. Have one student act as a timer and another as a recorder.
7. As soon as the metal is dropped in, start timing.
8. Using a suitable table in your results, record the volume of gas in the syringe every 30 seconds until gas is no longer produced, the syringe is full, or 10 minutes has passed (whichever occurs first).
9. Repeat the procedure with the other metals, taking care to rinse out the flask carefully each time with distilled water.

CAUTION

Wear safety glasses, gloves and a laboratory coat.

Results

1. Record your results using a suitable table. This will depend on the type of data you have collected (see method, step 8).
2. Using graph paper or software, plot the results for all of the metals on one set of axes. Put the volume of gas on the vertical axis and time on the horizontal axis.

Discussion

1. Identify the independent variable in this experiment.
2. Identify all the dependent variables that you recorded in this experiment.
3. Some of the variables in this investigation were not carefully controlled. Complete an evaluation table (refer back to table 4.14) to explain how these uncontrolled variables may have affected your results and conclusions.
4. Use your graph to list the five metals in increasing order of reactivity and explain your reasoning.
5. Write a word equation for the reaction of each of the metals with the acid. If no reaction occurred, write 'no reaction'.
6. To which general reaction type or types do reactions between metals and acids belong?

Conclusion

Write a conclusion for this investigation, linking back to the aim.

on Resources

eWorkbook	Metals and the activity series (ewbk-5019)
Video eLesson	Davey and potassium (eles-1773)
assesson	Additional automatically marked question sets

4.6 Exercise

learnon

To answer questions online and to receive **immediate feedback** and **sample responses** for every question, go to your learnON title at www.jacplus.com.au.

Select your pathway

LEVEL 1	LEVEL 2	LEVEL 3
Questions	Questions	Questions
1, 3, 4	2, 6, 7	5, 8, 9

Remember and understand

1. Name the gas produced in the reaction of a metal with hydrochloric acid.
2. Why is iron usually found in the form of a compound in the Earth's crust?
3. Identify the most reactive metal in the following pairs.
   a. Lithium and aluminium
   b. Manganese and zinc
   c. Magnesium and manganese
   d. Calcium and sodium
4. Outline what occurs in a displacement reaction. Provide one example of this type of reaction.

Apply and analyse

5. Explain why the reactivity of metals decreases from left to right across the periods of the periodic table.
6. Three metals are placed in hydrochloric acid: zinc, magnesium and copper. Which would you expect to produce hydrogen the fastest? Justify your response.
7. A piece of magnesium was placed in a solution of copper chloride. Describe the expected observations.

Evaluate and create

8. SIS A student runs a series of experiments to investigate the reactivities of metals. The student places a piece of metal in an ionic salt solution and observes whether a reaction occurs.

TABLE The reactivity of different metals and metal salts

	Na	Mg	Fe	Zn
NaCl		✗	✗	✗
$MgCl_2$	✓		✗	✗
$FeCl_2$	✓	✓		✓
$ZnCl_2$	✓	✓	✗	

✓ indicates a reaction occurred

✗ indicates no reaction occurred

A shaded cell indicates that no experiment was performed between a metal and the same metal salt.

a. Identify two observations that could have been made to indicate that a reaction occurred.
b. Which metal is the most reactive? Explain your answer with reference to the results.
c. Write a word equation for the reaction between magnesium and zinc chloride to form metal crystals and a colourless solution, including states.
d. Pieces of the four metals listed in the table are added to a solution of an unknown metal. A reaction is only observed with sodium (Na). Identify the metal using the activity series and explain your answer.
e. The student leaves the reaction test tubes overnight and observes that the pieces of iron (Fe) in the salt solutions now look orange/brown.
   i. Justify whether this indicates that displacement reactions have occurred.
   ii. Can you suggest an alternative explanation for this observation?

9. Silver is a precious metal that is not very reactive. Outline an experiment in which silver can be obtained using silver nitrate solution and copper.

Fully worked solutions and sample responses are available in your digital formats.

4.7 Finding the right formula

LEARNING INTENTION

At the end of this subtopic you will be able to deduce the formula of a variety of simple covalent and ionic compounds from the valency of their constituent elements.

4.7.1 Chemical ID

Chemicals are usually identified by both a name and a formula. Most people are able to recognise the formula of common compounds such as water (H_2O) and carbon dioxide (CO_2).

A chemical formula (plural *formulae*) is a shorthand way to write the name of an element or compound. It tells us the number and type of atoms that make up an element or compound. Writing the correct formula is of paramount importance in chemistry. Most chemical problems cannot be solved without the knowledge of chemical formulae.

4.7.2 It's elementary

Often the formula of a substance is simply the symbol for the element. Metals such as iron and copper, which contain only one type of atom, are identified simply by the symbol for that element (for example, Fe and Cu). Noble gases such as neon (Ne) have a similar formula.

Some non-metal elements, such as hydrogen, oxygen and nitrogen, exist as simple molecules. These molecules form when atoms of the same non-metal are joined together by covalent bonds. For example, the formula for the element hydrogen is H_2, indicating that two hydrogen atoms are joined together to make each molecule of hydrogen. A **molecular formula** is a way to describe the number and type of atoms that join to form a molecule. Some examples are shown in table 4.16.

TABLE 4.16 Some common non-metal molecules and their molecular formulae

Name	Formula
Hydrogen	H_2
Nitrogen	N_2
Chlorine	Cl_2
Bromine	Br_2
Oxygen	O_2

4.7.3 Formulae of compounds

The formula of a compound shows the symbols of the elements that have combined to make the compound and the ratio in which the atoms have joined together.

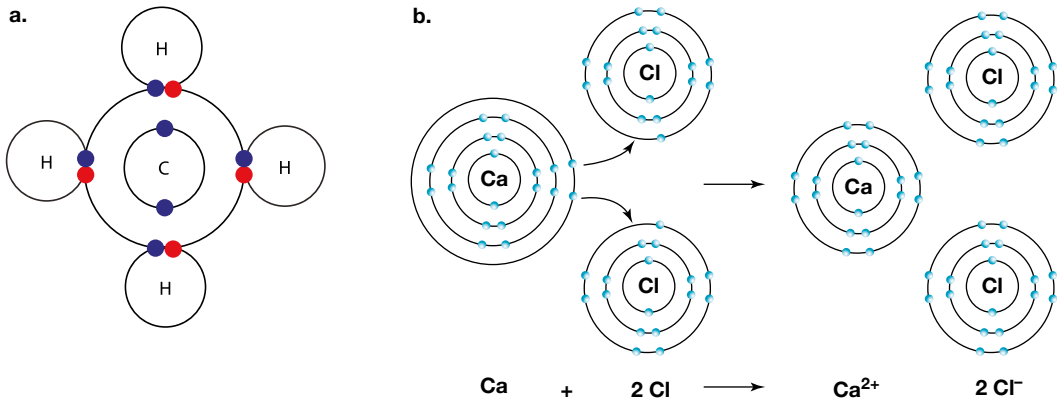

FIGURE 4.37 **a.** A molecule of methane with covalent bonding **b.** Ionic bonding in calcium chloride

For example, the chemical formula for the covalent compound methane, a constituent of natural gas, is CH_4 — one carbon atom for every four hydrogen atoms, shown in figure 4.37a.

The formula for the ionic compound calcium chloride, which is used as a drying agent, is $CaCl_2$ — two chloride ions for every calcium ion, shown in figure 4.37b.

4.7.4 Valency: formulae made easy

Knowledge of the **valency** of an element is essential if we wish to write formulae correctly.

The valency of an element is equal to the number of electrons that each atom needs to gain, lose or share to fill its outer shell. For example:

- A chlorine atom has only seven electrons in its outer shell, which can hold eight electrons. By gaining one electron, its outer shell becomes full. Chlorine therefore has a valency of one.
- A magnesium atom has two electrons in its outer shell. By losing two electrons, it is left with a full outer shell. Magnesium therefore has a valency of two.

A simple guide to remembering the valency of many elements is to remember which group in the periodic table they belong to. Table 4.17 provides a simple guide to the valency of many elements.

molecular formula a shorthand statement of the elements in a molecule showing the relative number of atoms of each kind of element

valency the number of electrons that each atom needs to gain, lose or share to fill its outer shell

TABLE 4.17 Valency of groups in the periodic table

Group	Number of valence electrons	Number of electrons to gain/lose	Valency
Group 1	1	Lose 1	1
Group 2	2	Lose 2	2
Group 13	3	Lose 3	3
Group 14	4	Gain/lose 4	4
Group 15	5	Gain 3	3
Group 16	6	Gain 2	2
Group 17	7	Gain 1	1

4.7.5 Writing formulae for and naming covalent compounds

While chemical formulae for covalent compounds can be determined in many ways (such as drawing diagrams or looking at the name), the following method is one technique that can be used.

To write the formula of a non-metal compound made up of only two elements, use the valency of each element and follow the steps shown.

Steps to determine the formulae for covalent compounds

1. Determine the valency of the elements involved.
2. Determine the ratio of atoms that need to combine so that each element can share the same number of electrons.
3. Write the formula using the symbols of the elements and writing the ratios as subscripts next to the element. (The number 1 can be left out because writing the symbol for the element implies that one atom is present.)

CASE STUDY: Examples of determining formulae for covalent compounds

Example 1

Write the formula for carbon dioxide.

Step 1	*Determine the valency of the elements involved.* Carbon has a valency of four; oxygen a valency of two. (That is, carbon needs to share four electrons, while oxygen needs to share two electrons.)
Step 2	*Determine the ratio of atoms that need to combine so that each element can share the same number of electrons.* A ratio of one carbon atom to two oxygen atoms would result in both sharing four electrons.
Step 3	*Write the formula using the symbols of the elements and writing the ratios as subscripts next to the element. (The number 1 can be left out because writing the symbol for the element implies that one atom is present.)* The formula for carbon dioxide is CO_2.

Example 2

Write the formula for phosphorus trichloride.

Step 1	*Determine the valency of the elements involved.* Phosphorus has a valency of three; chlorine has a valency of one.
Step 2	*Determine the ratio of atoms that need to combine so that each element can share the same number of electrons.* A ratio of one phosphorus atom to three chlorine atoms would result in both sharing three electrons.
Step 3	*Write the formula using the symbols of the elements and writing the ratios as subscripts next to the element.* The formula for phosphorus trichloride is PCl_3.

Example 3

Write the formula for dihydrogen monoxide (water).

Step 1	*Determine the valency of the elements involved.* Hydrogen has a valency of one; oxygen has a valency of two.
Step 2	*Determine the ratio of atoms that need to combine so that each element can share the same number of electrons.* A ratio of two hydrogen atoms to one oxygen atom would result in both sharing two electrons.
Step 3	*Write the formula using the symbols of the elements and writing the ratios as subscripts next to the element.* The formula for dihydrogen monoxide is H_2O.

Covalent compounds are usually named using a prefix to denote how many atoms of each element are present. This is important as some elements can combine to form a variety of different compounds.

TABLE 4.18 Naming covalent compounds

Number of atoms	Prefix	Examples
1	mono	CO — carbon monoxide NO — nitrogen monoxide
2	di	CO_2 — carbon dioxide NO_2 — nitrogen dioxide
3	tri	NH_3 — nitrogen trihydride PF_3 — phosphorus trifluoride
4	tetra	CCl_4 — carbon tetrachloride SiH_4 — silicon tetrahydride

Some exceptions to these rules exist:

- Mono is often omitted from the first term; for example, carbon monoxide is not usually called monocarbon monoxide.
- Some compounds have trivial (everyday) names that are used more frequently; for example, NH_3 is ammonia and H_2O is water.
- Another naming system is used for carbon compounds; for example, CH_4 is methane. This will be explored in VCE Chemistry as part of organic chemistry.

4.7.6 Writing formulae for ionic compounds

The formulae for ionic compounds can be written from knowledge of the ions involved in making up the compound. In ionic compounds, metal ions combine with non-metal ions. Tables 4.19 and 4.20 list common positive and negative ions and their names.

Ionic compounds are named by listing the cation (usually metal ion) first and the anion (a non-metal ion or a molecular ion) last. When the anion comprises a single element, the suffix is changed to ide. Sodium chloride (rather than sodium chlorine) is a handy example to remember and use as a guide.

Metals and cations

Metal atoms usually form cations (positive ions). The size of the positive charge on the ion is called its **electrovalency**. For example:

- a sodium ion has a charge of +1 (Na^+)
- a calcium ion has a charge of +2 (Ca^{2+})
- an aluminium ion has a charge of +3 (Al^{3+}).

Note that the hydrogen ion, although a non-metal ion, exists as a positive ion (H^+).

TABLE 4.19 Electrovalencies of some common cations

Size of the positive charge on an ion		
+1	**+2**	**+3**
Hydrogen (H^+)	Calcium (Ca^{2+})	Aluminium (Al^{3+})
Potassium (K^+)	Copper(II) (Cu^{2+})	Iron(III) (Fe^{3+})
Silver (Ag^+)	Iron(II) (Fe^{2+})	
Sodium (Na^+)	Lead (Pb^{2+})	
Ammonium (NH_4^+)	Magnesium (Mg^{2+})	
	Zinc (Zn^{2+})	

Some of the transition metals (for example, iron) have more than one electrovalency, as shown in table 4.19. The Roman numerals in brackets after the written names of iron and copper identify the electrovalency. Despite being transition metals, zinc and silver only form Zn^{2+} and Ag^+ ions so Roman numerals are not required.

Non-metals and anions

Non-metals usually form anions (negative ions). The size of the negative charges is the electrovalency of the ion. For example:

- a chloride ion has a charge of –1 (Cl^-)
- an oxide has a charge of –2 (O^{2-})
- a phosphide ion has a charge of –3 (P^{3-}).

electrovalency the number of positive or negative charges on an ion

TABLE 4.20 Electrovalencies of some common anions

Size of the negative charge on an ion		
–1	**–2**	**–3**
Bromide (Br^-)	Carbonate (CO_3^{2-})	Phosphate (PO_4^{3-})
Chloride (Cl^-)	Oxide (O^{2-})	Nitride (N^{3-})
Hydrogen carbonate (HCO_3^-)	Sulfate (SO_4^{2-})	
Hydroxide (OH^-)	Sulfide (S^{2-})	
Iodide (I^-)		
Nitrate (NO_3^-)		

Steps to determine the formulae for ionic compounds

1. Determine the electrovalency of the ions that comprise the compound and write down their symbols. List the cation and then the anion.
2. Determine the ratio of ions required in order to achieve electrical neutrality. (Remember compounds have no overall charge.)
3. Write the formula for the compound using the numbers in the ratios as subscripts. (Remember the number 1 does not need to be included.)

CASE STUDY: Examples of determining formulae for ionic compounds

Example 1

Write the formula for sodium chloride.

Step 1	*Determine the electrovalency of the ions that comprise the compound and write down their symbols. List the cation then the anion.* The symbol for the sodium ion is Na^+ and the symbol for the chloride ion is Cl^-.
Step 2	*Determine the ratio of ions required in order to achieve electrical neutrality. (Remember compounds have no overall charge.)* The ratio of negative to positive charges for sodium and chloride ions is 1 : 1. That is, it takes one negatively charged chloride ion to balance the charge of one positively charged sodium ion.
Step 3	*Write the formula for the compound using the numbers in the ratios as subscripts. (Remember the number 1 does not need to be included.)* The formula for the compound is NaCl.

Example 2

Write the formula for aluminium oxide.

Step 1	*Determine the electrovalency of the ions that comprise the compound and write down their symbols. List the cation then the anion.* The symbol for the aluminium ion is Al^{3+} and the symbol for the oxide ion is O^{2-}.
Step 2	*Determine the ratio of ions required in order to achieve electrical neutrality. (Remember compounds have no overall charge.)* The ratio of negative to positive charges for aluminium and oxide ions is 2 : 3. That is, it takes three negatively charged oxide ions to balance the charge of the two positively charged aluminium ions.
Step 3	*Write the formula for the compound using the numbers in the ratios as subscripts.* The formula for aluminium oxide is Al_2O_3.

There are also some more complex negative ions called **molecular ions** (or **polyatomic ions**), such as hydroxide ions (OH^-), carbonate (CO_3^{2-}) phosphate (PO_4^{3-}) and sulfate ions (SO_4^{2-}). These groups of atoms have an overall negative charge and are treated as a single entity.

molecular ions groups of atoms that have an overall charge and are treated as an entity; e.g. OH^-, SO_4^{2-}, NH_4^+

polyatomic ions another term for a molecular ions, in which a group of atoms have an overall charge

CASE STUDY: Examples of determining formulae for ionic compounds with polyatomic ions

Example

Write the formula for calcium phosphate.

Step 1	*Determine the electrovalency of the ions that comprise the compound and write down their symbols. List the cation then the anion.* The symbol for the calcium ion is Ca^{2+} and the symbol for the phosphate ion is PO_4^{3-}.
Step 2	*Determine the ratio of ions required in order to achieve electrical neutrality. (Remember compounds have no overall charge.)* The ratio of negative to positive charges for calcium and phosphate ions is 3 : 2. That is, it takes two negatively charged phosphate ions to balance the charge of the three positively charged calcium ions.
Step 3	*Write the formula for the compound using the numbers in the ratios as subscripts. Use brackets to show the polyatomic component.* The formula for calcium phosphate is $Ca_3(PO_4)_2$.

Note the use of brackets in the formula to show that more than one molecular ion is needed to balance the electric charge. If the brackets were not used for $Ca_3(PO_4)_2$ then the formula would be an absurd Ca_3PO_{42}.

Swap and drop

Another way to determine the ionic formula is by using the swap and drop rule.

1. Write the ions in the compound.
2. Swap the values of the ions.
3. Drop the number and make a subscript (to represent the number of atoms).

Notes:

- If part of the compound is polyatomic ensure brackets are used.
- If the numbers are identical, they cancel out.
- You do not need to write the number 1 for both charge or number of atoms, but it can help while doing the 'swap and drop'.

Barium nitride

Ba^{2+} N^{3-}

Ba^{2+} N^{3-}

Ba_3 N_2

Ba_3N_2

Calcium oxide

Ca^{2+} O^{2-}

Ca^{2+} O^{2-}

Ca_2 O_2

Same value so cancel out
CaO

Iron (II) nitrate

Fe^{2+} NO_3^-

Fe^{2+} NO_3^-

Fe $(NO_3)_2$

$Fe(NO_3)_2$

DISCUSSION

Imagine that no recognised system for naming elements and compounds existed. Describe some of the problems this would lead to.

ACTIVITY: The ionic compound formula game

Use the following to practise deriving the chemical formulae for ionic compounds.

- Create a set of playing cards with the name and valency of each of the cations and anions listed in tables 4.19 and 4.20. You need at least four identical cards for each ion.
- Organise a group of four students to play the card game. The aim of this game is to collect as many cards as possible by producing compounds with correct chemical formulae.
- Shuffle the cards and distribute them to the players.
- The dealer puts down one card.
- The rest of the players try to produce a chemical formula using their cards. The first person to come up with a correct chemical formula wins the hand and keeps the cards. They are put aside until the end of the game. The dealer will decide the winner of the hand.
- The person to the left of the dealer then puts down one of their cards.
- The other players in the game now try to produce a chemical formula using the cards they have in their hands. Again, the person to come up with a correct chemical formula wins that hand and the cards are put aside until the end of the game.
- The game continues moving to the next person until no one is able to produce a chemical formula. The game stops at this point.
- Each player then counts the number of cards they have produced formulae with. The winner is the person with the most cards.

Discuss and explain

1. Write a list of the formulae and the name of the compounds formed.
2. What is the best strategy to win the game?
3. Did you find the game useful in learning the formulae of compounds? Explain.

on Resources

eWorkbook	Chemical formulae (ewbk-5021)
assesson	Additional automatically marked question sets

4.7 Exercise

learnon

To answer questions online and to receive **immediate feedback** and **sample responses** for every question, go to your learnON title at www.jacplus.com.au.

Select your pathway

LEVEL 1	LEVEL 2	LEVEL 3
Questions	Questions	Questions
1, 2, 3, 7, 10	4, 8, 11, 12, 14	5, 6, 9, 13, 15

Remember and understand

1. Identify two pieces of information that are available in a chemical formula.
2. Write the symbols for the following elements: sodium, hydrogen, potassium, lead, iodine and sulfur.
3. Write the names of the elements present in each of the following compounds.
   a. HNO_3
   b. $NaHCO_3$
   c. FeS
4. Define the following terms.
   a. The valency of an element
   b. The electrovalency of an element

5. Complete the following table comparing valency and electrovalency.

TABLE Differences between valency and electrovalency

	Valency	Electrovalency
Type of bonding		
Is a sign for charge included?		

Apply and analyse

6. The chloride ion has the same valency as the sodium ion. However, it has a different electrovalency. Why?
7. Write down the valencies for the following elements: sodium, hydrogen, lead, iodine, magnesium and sulfur.
8. How many chloride (Cl^-) ions would be required to combine with each of the following ions to form an ionic compound?
   a. Calcium (Ca^{2+})
   b. Aluminium (Al^{3+})
   c. Silver (Ag^+)
9. What is the electrovalency of the cation in each of the following compounds?
   a. $FeCl_2$
   b. SnO_2
10. Consider the following formulae: H_2S, KBr, PF_3, and CCl_4. Write the names of these compounds.
11. Write a formula for each of the following.
   a. oxygen gas
   b. chlorine gas
   c. lead
   d. nitrogen monoxide
   e. zinc oxide
   f. potassium sulfate
   g. calcium hydroxide
   h. magnesium phosphate
12. Name the following compounds.
   a. NH_4Cl
   b. KI
   c. $Al(NO_3)_3$
   d. $Fe(OH)_3$
   e. $KHCO_3$
   f. $MgCO_3$
   g. HNO_3
   h. $(NH_4)_3PO_4$

Evaluate and create

13. The following ions can combine in different ways to form many compounds. Write the formulae and names of 10 compounds using the ions listed. You must use each ion twice. *Hint:* iron and copper are transition metals.
   - Na^+
   - Fe^{3+}
   - Li^+
   - Cu^{2+}
   - Al^{3+}
   - Cl^-
   - OH^-
   - N^{3-}
   - O^{2-}
   - SO_4^{2-}
14. Using a clearly labelled diagram, explain why group 18 is not listed in table 4.17 showing valency of groups in the periodic table.
15. SIS Research the ingredients of five different chemicals (that you haven't heard of) listed in the ingredients for your shampoo. Find out the formula for each of these and identify if they have covalent or ionic bonding.

Fully worked solutions and sample responses are available in your digital formats.

4.8 Thinking tools — Concept maps and mind maps

4.8.1 Tell me

What is a concept map?

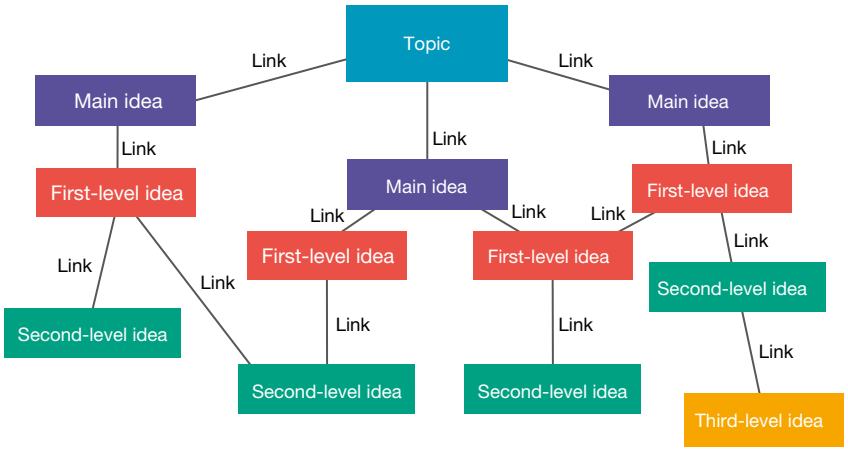

FIGURE 4.38 Concept map

A concept map is a flowchart that shows an understanding of different interconnected ideas, linking the topic to main ideas, and concepts within those ideas. An example of a concept map is shown in figure 4.38.

It is also known as a knowledge map or concept web. It allows you to focus on two main questions:

- What do I understand about this particular topic?
- How do ideas link in this topic?

What is a mind map?

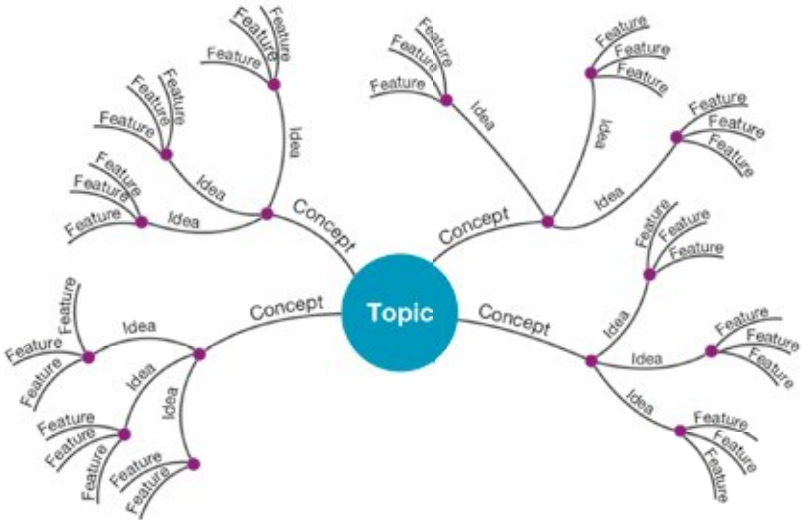

FIGURE 4.39 Mind map

A mind map is similar to a concept map, and allows you to show the hierarchy of ideas within a topic. An example of a mind map is shown in figure 4.39.

Mind maps are also referred to as model maps, memory maps, brain maps or learning maps, and not only show ideas, but also features of each of these.

A mind map allows for the summary of ideas and features in a topic.

How are concept maps and mind maps different?

Both mind maps and concept maps show the structure of a topic in a hierarchical way. While concept maps are usally organised horizontally, mind maps radiate from a central idea. Concept maps often show links and relationships between different ideas more clearly, whereas a mind map tends to separate out ideas in groups.

4.8.2 Show me

Creating a concept map

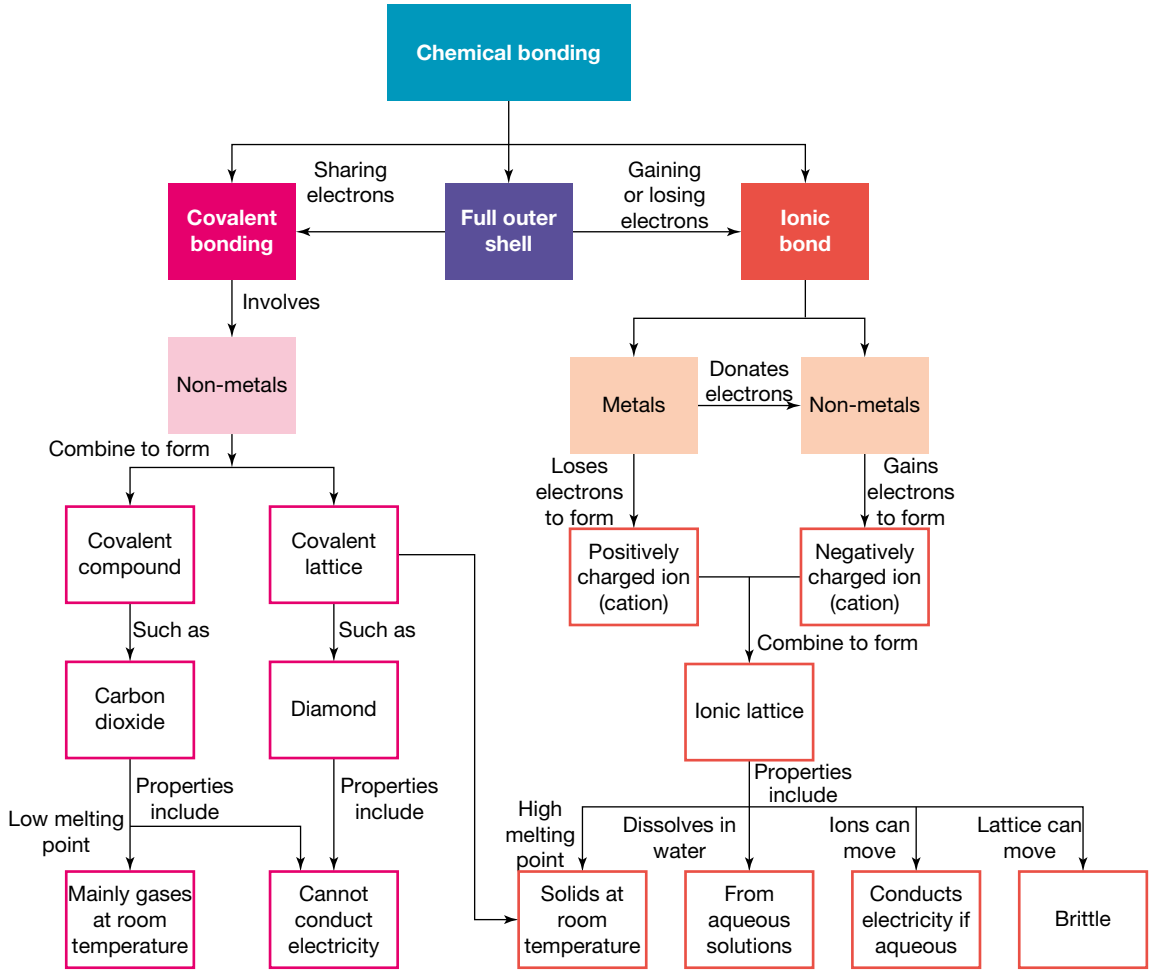

FIGURE 4.40 Sample concept map on chemical bonding

To create a concept map, such as the one shown in figure 4.40, complete the following steps.

1. On small pieces of paper, write down all the ideas you can think of about a particular topic (you may also do this digitally).
2. Start with your topic and place this at the top of your page.
3. Select the most important ideas and arrange them under your topic. Link these main ideas to your topic and write the relationship along the link.
4. Choose ideas related to your main ideas and arrange them in order of importance under your main ideas, adding links and relationships.
5. When you have placed all your ideas, try to add links between the branches and write in the relationships.

Creating a mind map

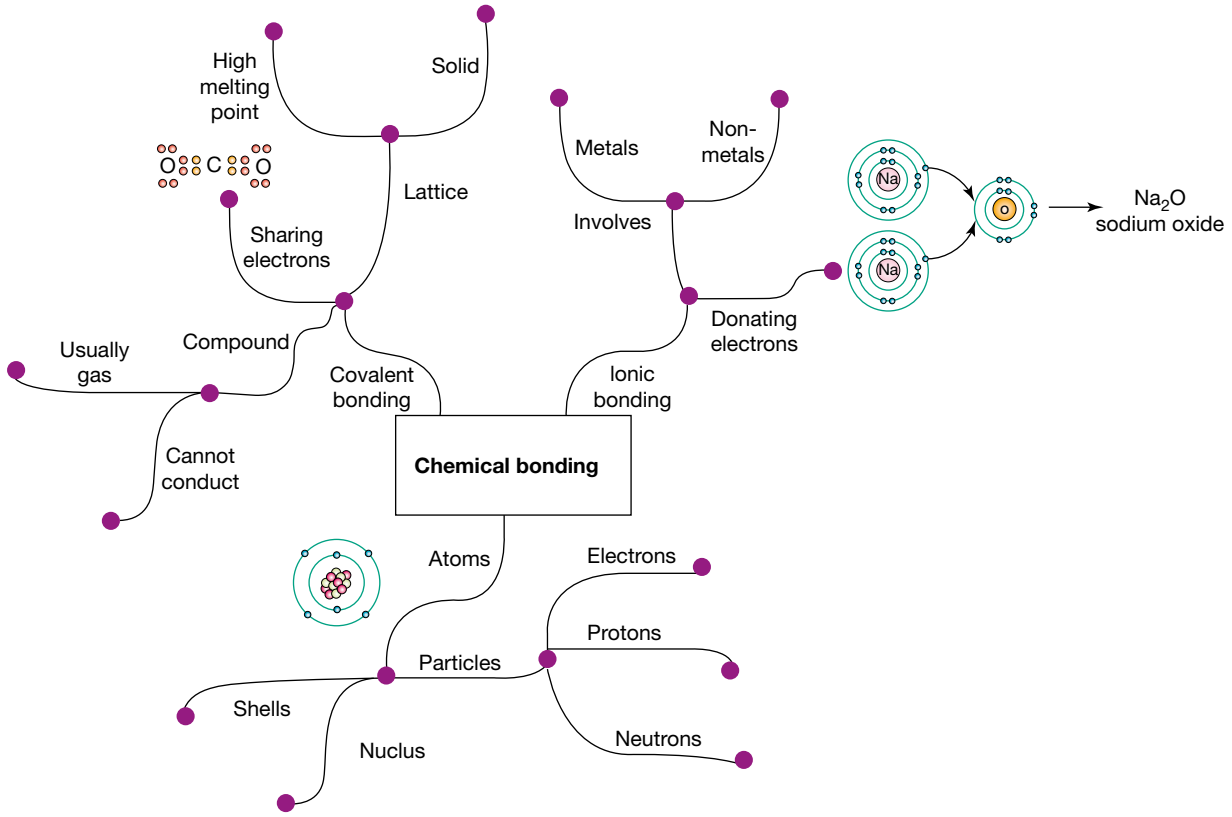

FIGURE 4.41 Sample mind map on chemical bonding

To create a mind map, such as the one shown in figure 4.41, complete these steps.

1. Start with your topic and place this in the centre and draw a number of lines branching out from it.
2. On small pieces of paper, write down all the ideas you can think of about a particular topic.
3. Select the most important ideas and write one on each branch.
4. Draw a number of lines branching from these main ideas.
5. Think of words or terms related to each of the key ideas, continuing to add branches until you run out of ideas.

4.8.3 Let me do it

4.8 ACTIVITIES

1. A concept map can be used to illustrate some of the important ideas associated with the atom and the links between them. Copy the concept map shown for the atom into your workbook and complete it by adding links between the ideas.
2. Create a concept map to illustrate ideas and links related to the following.
   a. The structure of the atom
   b. The periodic table
3.

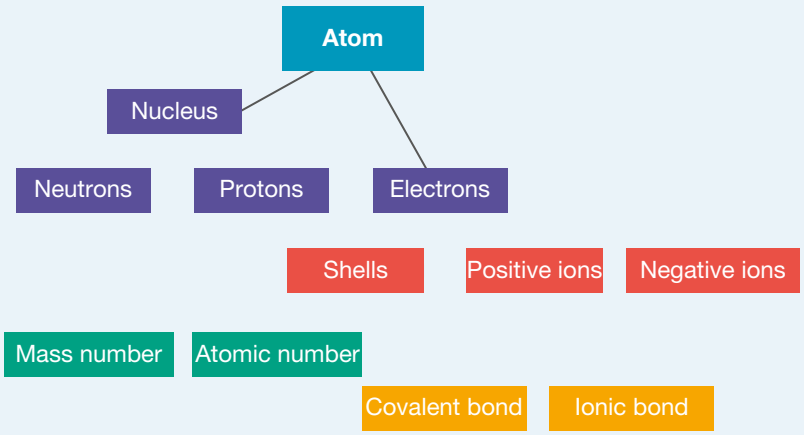

Create a mind map to represent your knowledge of metals, non-metals and metalloids.

Fully worked solutions and sample responses are available in your digital formats.

4.9 Project — The mystery metal

4.9.1 Scenario

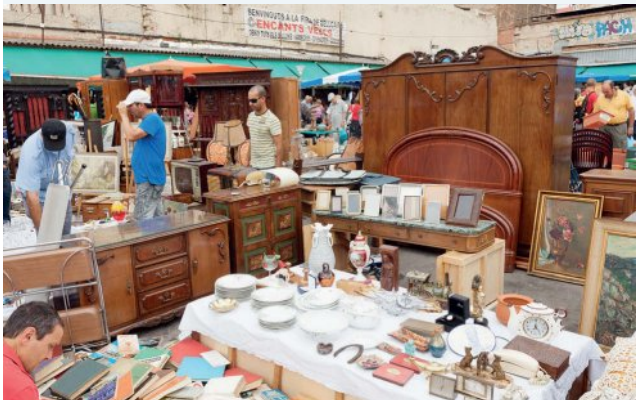

FIGURE 4.42 What mysteries hide in a junk shop?

Your eccentric aunt loves combing through junk shops in search of overlooked treasures, and every time you spend a day with her she makes you go into one grubby store smelling of mangy mink coats after another. One day during the school holidays, you are wandering idly in one of these old junk shops while your aunt haggles with the owner about the price for an old vase. You find a lump of metal in a drawer of an old dresser. The shopkeeper says that you can keep it and you put it in your pocket. Occasionally over the next few days you wonder what the metal is. Is it something valuable like platinum, or useful like aluminium? Or is it just an old lump of lead? By the end of the holidays, you've forgotten all about the lump of mystery metal.

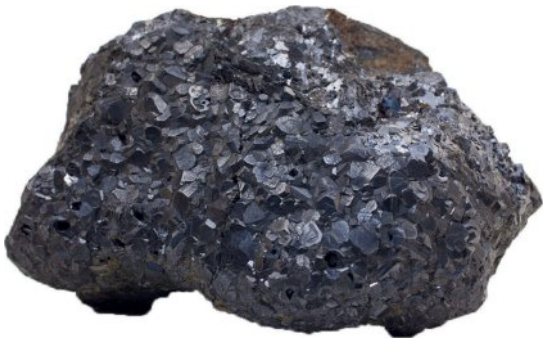

FIGURE 4.43 Can you identify a mystery metal?

When you get back to school, your science teacher announces that everyone in your class is to enter a competition that the Australian Chemistry Teachers Association is running. The competition requires you to write an online 'choose your own adventure' story that has a chemistry theme. You and your friends are scratching your heads trying to come up with an idea when, suddenly, you remember that lump of mystery metal you found in the junk shop. Maybe you could use that as the theme for your competition entry …

4.9.2 Your task

Either on your own or as part of a group, develop a 'choose your own adventure' story exploring the identification of the mystery metal. Create a series of interconnected PowerPoint slides that can be uploaded. A player starting at the first screen will advance through a storyline according to the choices they make at each slide. The choices will relate to various chemical and physical characteristics of the metal. The right sequence of choices will eventually lead to the correct identification of the mystery metal.

on Resources

ProjectsPLUS The mystery metal (pro-0113)

4.10 Review

Access your topic review eWorkbooks

Topic review Level 1	Topic review Level 2	Topic review Level 3
ewbk-4990	ewbk-4994	ewbk-4992

on Resources

4.10.1 Summary

The periodic table

- The periodic table shows all discovered elements in order of their atomic number or number of protons.
- Because atoms are electrically neutral, the number of protons in an atom is the same as the number of electrons.
- The mass number of an atom is the sum of the number of protons and neutrons in the atom (the particles within the nucleus of the atom).
- The columns in the periodic table are known as groups. Elements in similar groups have similar physical and chemical properties.
- The periodic table can be split into metals, metalloids and non-metals.
- Metals are towards the left of the periodic table, and are mostly solid at room temperature, good conductors, malleable, lustrous and ductile.
- Non-metals are towards the right of the periodic table, and are dull, brittle and poor conductors. Many non-metals are gases.
- Metalloids are found between metals and non-metals on the periodic table and have properties of both metals and non-metals.

Electrons, electron configuration and shells

- Electrons are constantly moving and behave as a cloud of negative charge.
- An electron shell diagram is a simplified model of an atom, showing electrons arranged in a series of energy levels around the nucleus known as shells.
- The maximum number of electrons in each shell can be calculated using the rule $2n^2$, where n is the number of the shell.
- The arrangement of electrons for each element can be written as an electron configuration; for example, sodium is written as 2,8,1.

Ionic bonding — Give and take

- Atoms want to gain or lose electrons to have a full outer shell (eight for most shells, except the first shell, which has a maximum of two) in order to become stable.
- Bonding involves outer shell electrons known as valence electrons.
- Ionic bonding occurs between metals and non-metals, in which metals give up electrons to non-metals.
- In ionic bonding, metals become positively charged cations (such as calcium becoming Ca^{2+}) and non-metals becoming negatively charged anions (such as oxygen becoming O^{2-})
- Ionic compounds are usually solid at room temperature, with high melting points. They are brittle when a force is applied, can dissolve to form aqueous solutions and conduct electricity when aqueous.

Covalent bonding — When sharing works best

- Covalent bonding occurs between non-metals.
- As non-metals wish to gain electrons, they can share electrons to gain full outer shells.
- Electron dot diagrams can assist in illustrating covalent bonds by showing the sharing of the outer shell electrons.
- Electrons that are shared are known as bonding pairs. Those that are not shared are known as non-bonding pairs or lone pairs.

The reactivity of metals

- Different metals have different reactivities. This is shown using an activity (or reactivity) series.
- The activity series places the elements in decreasing order of reactivity:

$$\text{Li} \rightarrow \text{K} \rightarrow \text{Na} \rightarrow \text{Ca} \rightarrow \text{Mg} \rightarrow \text{Al} \rightarrow \text{Mn} \rightarrow \text{Cr} \rightarrow \text{Zn} \rightarrow \text{Fe} \rightarrow \text{Ni} \rightarrow \text{Sn} \rightarrow \text{Pb} \rightarrow \text{H} \rightarrow \text{Cu} \rightarrow \text{Hg} \rightarrow \text{Ag} \rightarrow \text{Au} \rightarrow \text{Pt.}$$

Finding the right formula

- When naming covalent compounds, prefixes are used to name compounds, so CCl_4 is known as carbon tetrachloride.
- When determining the formula for covalent compounds, the valency of each atom needs to be considered.
- When naming ionic compounds, the metal component forms the first part of the name and the non-metal forms the second part of the name. The ending of the non-metal is changed to -ide.
- When determining the formula for ionic compounds, the electrovalencies need to be used to determine the number of each ion required to give an overall neutral charge.

4.10.2 Key terms

activity series a classification of metals in decreasing order of reactivity
alkali metals very reactive metals in group 1 of the periodic table
alkaline earth metals reactive metals in group 2 of the periodic table
alloy a mixture of several metals or a mixture of a metal and a non-metal
anions atoms that have gained electrons to become negatively charged ions
aqueous solutions solutions in which water is the solvent
atoms very small particles that make up all things
atomic number the number of protons in the nucleus of an atom
bonding electrons shared electrons holding two atoms together
brittle breaks easily into many pieces
cations atoms that have lost electrons to become positively charged ions
conductors materials that allow electric charge to flow through them
covalent bond a shared pair of electrons holding two atoms together
covalent compounds compounds in which the atoms are held together by covalent bonds
displacement reactions chemical reactions involving the transfer of electrons from the atoms of a more reactive metal to the ions of a less reactive metal
double covalent bond a covalent bond involving the sharing of two pairs of electrons
ductile capable of being drawn into wires or threads; a property of most metals
duet rule the tendency of elements that only contain electrons in shell 1 to gain electrons to have two
electron very light, negatively charged particle inside an atom that moves around the central nucleus
electron configuration an ordered list of the number of electrons in each electron shell, from inner (low energy) to outer (higher energy) shells
electron dot diagrams diagrams using dots to represent the electrons in the outer shell of atoms and to show the bonds between atoms in molecules
electron shell diagram a diagram showing electrons in their shells around the nucleus of an atom
electrostatic attraction the attraction between two oppositely charged bodies
electrovalency the number of positive or negative charges on an ion
elements pure substances made up of only one type of atom
excited state the highest energy state of an atom, in which electrons jump to a higher shell
flame test a type of test in which an element is heated so the atom moves from a ground state to an excited state, and releases coloured light as the electrons fall back down
ground state the lowest energy state of an atom
groups columns of the periodic table containing elements with similar properties
halogens non-metal elements in group 17 of the periodic table
ionic bond an attractive force between ions with opposite electrical charge
ionic compounds compounds containing positive and negative ions held together by the electrostatic force

ions atoms that have lost or gained electrons and carry an electrical charge
isotopes atoms of the same element that differ in the number of neutrons in the nucleus
lattice a structure in which particles are bonded to each other to form crystal structures
lustre the shiny appearance of many metals
malleable able to be beaten, bent or flattened into shape
mass number the number of protons and neutrons in the nucleus of an atom
metals elements that conduct heat and electricity and are shiny solids that can be made into thin wires and sheets
metalloids elements that have features of both metals and non-metals
mineral ores rocks mined to obtain a metal or other chemical within them
molecules small particles of a chemical substance consisting of one or more types of atoms
molecular formula a shorthand statement of the elements in a molecule showing the relative number of atoms of each kind of element
molecular ions groups of atoms that have an overall charge and are treated as an entity; e.g. OH^-, SO_4^{2-}, NH_4^+
network lattice a lattice in which each atom is covalently bonded to adjacent atoms
neutron uncharged particle found in the nucleus of an atom
noble gases elements in the last column of the periodic table that are unreactive
non-bonding pairs electron pairs not involved in covalent bonding (also known as lone pairs)
non-metals elements that do not conduct electricity or heat and usually have a lower boiling and melting point than metals
nucleus the central part of an atom, made up of protons and neutrons
octet rule the tendency of atoms to gain or lose electrons to have eight in their outer shell
periods rows of elements on the periodic table
periodic law elements with similar properties occur at regular intervals when all elements are listed in order of atomic weight
periodic table the table listing all known elements, grouped according to their properties and in order of the number of protons in their nucleus
polyatomic ions another term for a molecular ions, in which a group of atoms have an overall charge
proton a positively charged particle found in the nucleus of an atom
relative atomic mass a number that compares the mass of atoms to an agreed mass of a carbon-12 isotope
shells energy levels surrounding the nucleus of an atom into which electrons are arranged
single covalent bond a covalent bond involving the sharing of one pair of electrons
smelting the production of a metal in its molten state
structural formula a diagram showing the arrangement of atoms in a substance with covalent bonds drawn as dashes
symbols one- or two-letter code(s) used for the elements
triple covalent bond a covalent bond involving the sharing of three pairs of electrons
transition metal block a block of metallic elements in the middle of the periodic table
valence electrons outer shell electrons involved in chemical reactions
valency the number of electrons that each atom needs to gain, lose or share to fill its outer shell
weighted mean the average mass of an element that is calculated from the percentage of each isotope in nature

on Resources

Digital document	Key terms glossary (doc-34955)
eWorkbooks	Study checklist (ewbk-4996) Literacy builder (ewbk-4997) Crossword (ewbk-4999) Word search (ewbk-5001)
Practical investigation eLogbook	Topic 4 Practical investigation eLogbook (elog-0594)

4.10 Exercise

learnON

To answer questions online and to receive **immediate feedback** and **sample responses** for every question, go to your learnON title at www.jacplus.com.au.

Select your pathway

LEVEL 1	LEVEL 2	LEVEL 3
Questions	Questions	Questions
1, 2, 4, 5, 6, 7, 8, 11	3, 9, 10, 12, 13, 16, 17	14, 15, 18, 19, 20, 21

Remember and understand

1. Explain why it is more useful to display the elements as a periodic table than as a list.
2. The periodic table is an arrangement of all the known elements. What information is given by the group and period numbers on the periodic table?
3. SIS Explain how the periodic table has helped chemists of both the past and present when they are searching for new elements.
4. Explain why water does not appear in the periodic table.
5. To which group of elements in the periodic table does the neon used in lighting belong?
6. List three properties that all (or almost all) metals have in common.
7. List three properties that most solid non-metals have in common.
8. As you move down the groups in the periodic table, state the reactivity change for the following.
   a. Metals
   b. Non-metals

Apply and analyse

9. Complete the following table for atoms of each element.

TABLE The sub-atomic particles and nuclide symbols of different elements

Nuclide symbol	Atomic number	Mass number	Protons	Neutrons	Electrons
a. $^{28}_{14}Si$	14	28		14	
b.	25	55			25
c.	79			118	
d.		207			82
e.				150	94

10. As you move across the periodic table, describe the changes that occur in the following. Explain the reason for each of these trends.
    a. Atomic number
    b. Mass number
    c. Melting points
    d. Metallic character
11. Although they look very different from each other and have very different uses, arsenic, germanium and silicon belong to the group of elements known as metalloids. Describe how metalloids are different from all of the other elements in the periodic table, using clear examples.
12. Write the formula for the following substances.
    a. Lead
    b. Carbon
    c. Oxygen gas
    d. Aluminium oxide
    e. Sodium fluoride
    f. Calcium carbonate
    g. Zinc chloride
    h. Iron(II) sulfide
    i. Sulfur dioxide

13. Copy and complete the following table for the electron configuration of different atoms.

TABLE Electron configuration of different atoms

Name	Symbol	Atomic number	Electron configuration
a. Lithium		3	2,1
b.	C	6	
c.			2,6
d. Neon			
e.	Na		
f.		13	
g.			2,8,5
h. Chlorine			
i.	K		2,8,8,1
j.	Ca	20	

14. Copy and complete the following table.

TABLE Electron configuration of different ions

Ion name	Ion symbol	Atomic number	Electron configuration
a.		3	2
b.	Na^+		
c.		12	2,8
d.	N^{3-}		
e.		9	2,8
f. Sulfide ion			

15.

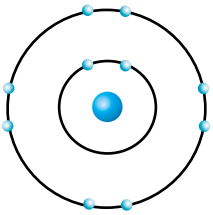

The electron shell diagram shown has its first two shells filled. It could represent a neutral atom, a positive ion or a negative ion. Identify the names and symbols of the atom or ion if it represents the following.
    a. A neutral atom (identify one)
    b. A positive ion (identify two)
    c. A negative ion (identify two)

16. Copy and complete the following table.

TABLE Names and formulae of different ionic compounds

Name	Formula
a. Lithium fluoride	
b. Potassium nitride	
c.	MgO
d. Copper(II) chloride	
e.	$Ca(NO_3)_2$
f.	Na_2S
g. Ammonium chloride	
h.	Fe_2O_3

Evaluate and create

17. Name and draw electron dot diagrams for the following covalent compounds.
    a. HCl b. H_2O c. NH_3 d. CH_4 e. CO_2
18. State and explain the different melting points of ionic and covalent molecular compounds. Use clearly labelled diagrams to show this.
19. a. Explain why you are more likely to find pure gold than pure copper in the ground.
    b. Research and outline the locations of at least three copper and three gold mines in Australia.
20. Displacement reactions can be used to determine the reactivity of different metals.
    a. Use the activity series to predict whether a reaction will occur for each of the combinations shown in the following table. In each case a piece of metal is added to an ionic solution. A shaded cell indicates that no experiment was performed for this combination.
       - Use a ✓ to indicate that a reaction will occur.
       - Use a ✗ to indicate that no reaction will occur.

TABLE Reactions between metals and metal salts

	Cu	Ag	Sn	Ca
$Cu(NO_3)_2$				
$AgNO_3$				
$Sn(NO_3)_2$				
$Ca(NO_3)_2$				

    b. Which of the metals listed could be added to a solution of silver nitrate to produce silver crystals?
    c. Write a word equation for the reaction between any of the metals from part (b) and silver nitrate. States, symbols, and Roman numerals are not required.
21. All atoms of the element magnesium have 12 protons. Of those atoms, 80 per cent have 12 neutrons. The relative atomic mass of magnesium is 24.3.
    a. State the atomic number of magnesium.
    b. What is the mass number of most magnesium atoms?
    c. Explain why all magnesium atoms don't have the same mass number.
    d. Predict whether there are likely to be more magnesium atoms with a mass number of 23 or 25 on Earth. Explain your answer.

Fully worked solutions and sample responses are available in your digital formats.

on Resources

eWorkbook Reflection (ewbk-3038)

teachon

Test maker
Create customised assessments from our extensive range of questions, including teacher-quarantined questions. Access the assignments section in learnON to begin creating and assigning assessments to students.

RESOURCE SUMMARY

on Resources

Below is a full list of **rich resources** available online for this topic. These resources are designed to bring ideas to life, to promote deep and lasting learning and to support the different learning needs of each individual.

4.1 Overview

eWorkbooks
- Topic 4 eWorkbook (ewbk-4985)
- Starter activity (ewbk-4987)
- Student learning matrix (ewbk-4989)

Video eLesson
- The atom (eles-1775)

Interactivity
- Model of the atom (int-5797)

Practical investigation eLogbooks
- Topic 4 Practical investigation eLogbook (elog-0594)
- Investigation 4.1: Modelling an atom (elog-0596)

4.2 The periodic table

Digital document
- Blank periodic table (doc-34956)

eWorkbooks
- The structure of the atom (ewbk-5003)
- Periodic table (ewbk-5005)
- Elements and atomic numbers (ewbk-5007)
- Trends in the periodic table (ewbk-5009)

Video eLessons
- The unusual properties of mercury (eles-4184)
- Malleability (eles-2033)

Interactivities
- Periodic table (int-0758)

Practical investigation eLogbooks
- Investigation 4.2: Chemical properties of metals and non-metals (elog-0598)
- Investigation 4.3: Comparing properties of two metal families (elog-0600)

Weblink
- Periodic table trends

4.3 Electrons, electron configuration and shells

eWorkbooks
- Electron shells (ewbk-5011)
- Electron configuration (ewbk-5013)

Video eLesson
- Flame tests (eles-2712)

Interactivities
- Shell-shocked (int-0676)
- Electron shells (int-5798)

Practical investigation eLogbook
- Investigation 4.4: Flame tests (elog-0604)

4.4 Ionic bonding — Give and take

eWorkbook
- Ionic bonding (ewbk-5015)

Interactivities
- Pass the salt (int-0675)
- Forming ions (int-5799)
- Forming ionic compounds (int-5800)
- Ionic models (int-6351)

4.5 Covalent bonding — When sharing works best

eWorkbook
- Covalent molecules (ewbk-5017)

4.6 The reactivity of metals

eWorkbook
- Metals and the activity series (ewbk-5019)

Video eLesson
- Davey and potassium (eles-1773)

Practical investigation eLogbooks
- Investigation 4.5: Investigating reactivity (elog-0606)
- Investigation 4.6: Quantified reactivity (elog-0608)

4.7 Finding the right formula

eWorkbook
- Chemical formulae (ewbk-5021)

4.9 Project — The mystery metal

ProjectsPLUS
- The mystery metal (pro-0113)

4.10 Review

Digital document
- Key terms glossary (doc-34955)

eWorkbooks
- Topic review Level 1 (ewbk-4990)
- Topic review Level 2 (ewbk-4992)
- Topic review Level 3 (ewbk-4994)
- Study checklist (ewbk-4996)
- Literacy builder (ewbk-4997)
- Crossword (ewbk-4999)
- Word search (ewbk-5001)
- Reflection (ewbk-3038)

Practical investigation eLogbook
- Topic 4 Practical investigation eLogbook (elog-0594)

To access these online resources, log on to **www.jacplus.com.au**.

5 Chemical reactions

LEARNING SEQUENCE

5.1 Overview 354
5.2 Chemical formulae and equations 356
5.3 Precipitation reactions 360
5.4 Dangerous goods and hazardous substances 366
5.5 Types of chemical reactions 372
5.6 Batteries and electrolysis 379
5.7 Producing salts 382
5.8 Fuels and hydrocarbons 386
5.9 Polymers 392
5.10 Rates of reaction 397
5.11 Thinking tools — Target maps 402
5.12 Project — Flavour fountain 404
5.13 Review 405

5.1 Overview

Numerous **videos** and **interactivities** are embedded just where you need them, at the point of learning, in your learnON title at www.jacplus.com.au. They will help you to learn the content and concepts covered in this topic.

5.1.1 Introduction

Engineers developing polymers for spacesuits or the next generation of passenger aircraft need knowledge and understanding of chemical reactions to produce new materials that are strong, light and capable of resisting high temperatures. Other useful substances and materials such as fuels, metals and pharmaceuticals are also products of chemical reactions.

Chemical reactions can be seen everywhere! They can be subtle — such as a minor change in temperature in an icepack. They can be spectacular — such as the reaction between sulfuric acid and icing sugar shown in the video eLesson. Regardless, chemical reactions are vital in all aspects of our life, resulting in the creating of new substances.

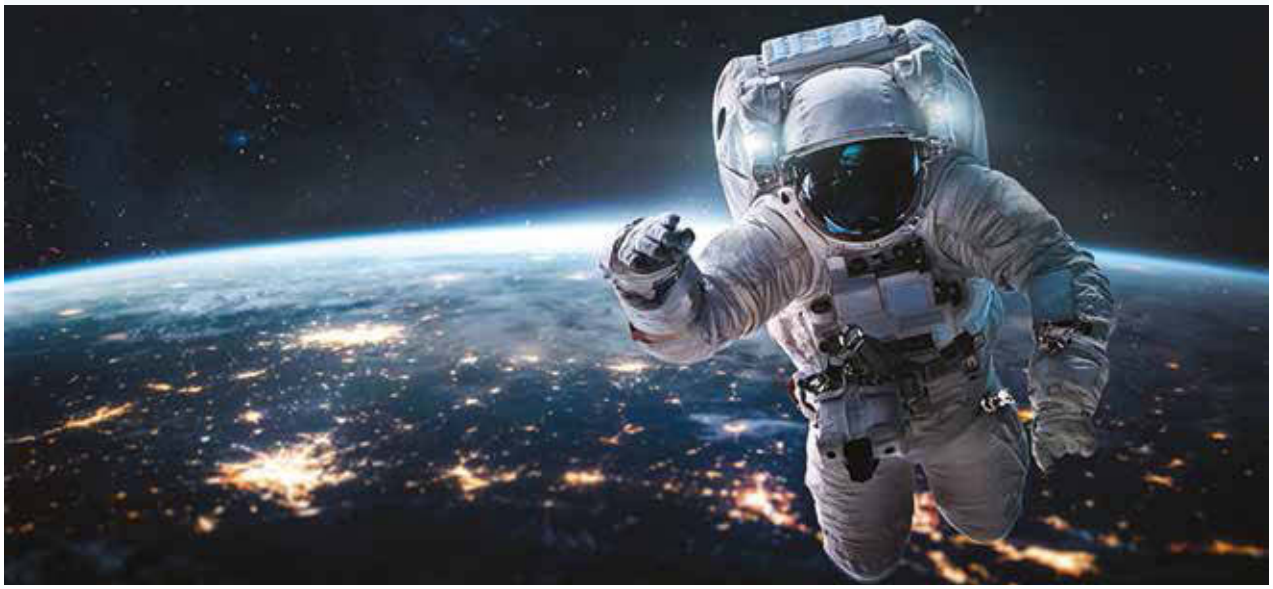

FIGURE 5.1 When developing polymers for spacesuits, engineers produce new materials that are light and capable of resisting high temperatures.

on Resources

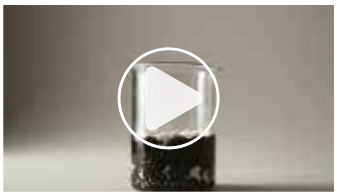

Video eLesson Chemical reactions (eles-4172)

Watch this video to observe the reaction of the acid dehydration of sugar. In this reaction, concentrated sulfuric acid is poured onto icing sugar. The clip shows this highly exothermic, heat-producing reaction and the production of black carbon.

5.1.2 Think about chemical reactions

1. How does zinc slow down the rusting of iron?
2. Spectacles that can turn into sunglasses — how do they do it?
3. Bottled gas, candle wax and petrol all come from one substance. What is it?
4. Cow manure to replace petrol — how is that possible?
5. In what part of your body do you find catalytic catalase?
6. What do plastic fruit juice containers, a toilet seat and a $100 note have in common?
7. Why are some plastics harder than others?

5.1.3 Science inquiry

Chemical reactions

You would already be quite familiar with common chemical reactions. Answer the questions below to review your knowledge.

Remember and explain

1. Each of the photos in figures 5.2 to 5.4 depicts an energy transformation that occurs as a result of a chemical reaction.
   a. What one word name is given to all three chemical reactions?
   b. Which of the chemical reactions are exothermic?
   c. Name the one reactant that participates in all three chemical reactions.
   d. Identify the fuel in each of the three chemical reactions.
   e. Identify one chemical product of the reactions depicted in figures 5.2 and 5.4.
   f. Name one chemical product that results from the reaction in figure 5.3.

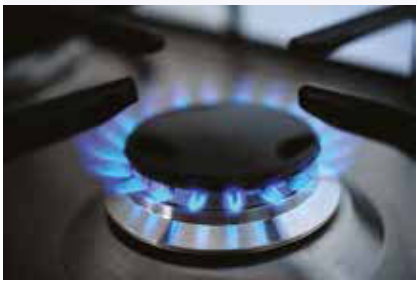

FIGURE 5.2 A natural gas element on a stovetop

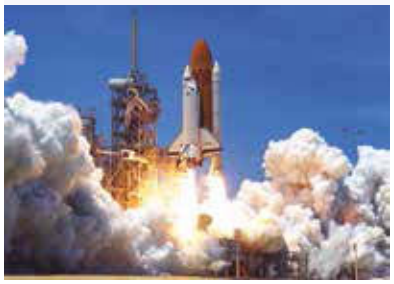

FIGURE 5.3 The launch of a spacecraft

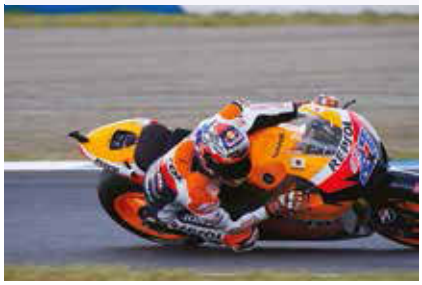

FIGURE 5.4 A motorbike burning petrol

2. Chemical reactions take place in all living things to keep them alive.
   a. Which chemical reaction takes place in all green plants in the presence of sunlight?
   b. Identify the only solid product of the chemical reaction referred to in part (a).
   c. Name the chemical reaction that takes place in every cell of all animals to transform stored energy to other forms of energy.

Inside chemical reactions

Chemical reactions take place when the bonds between atoms are broken and new bonds are formed. This creates a new arrangement of atoms and therefore at least one new substance.

3. Explain what happens to the chemical bonds during the chemical reaction between oxygen and hydrogen as illustrated in figure 5.5.

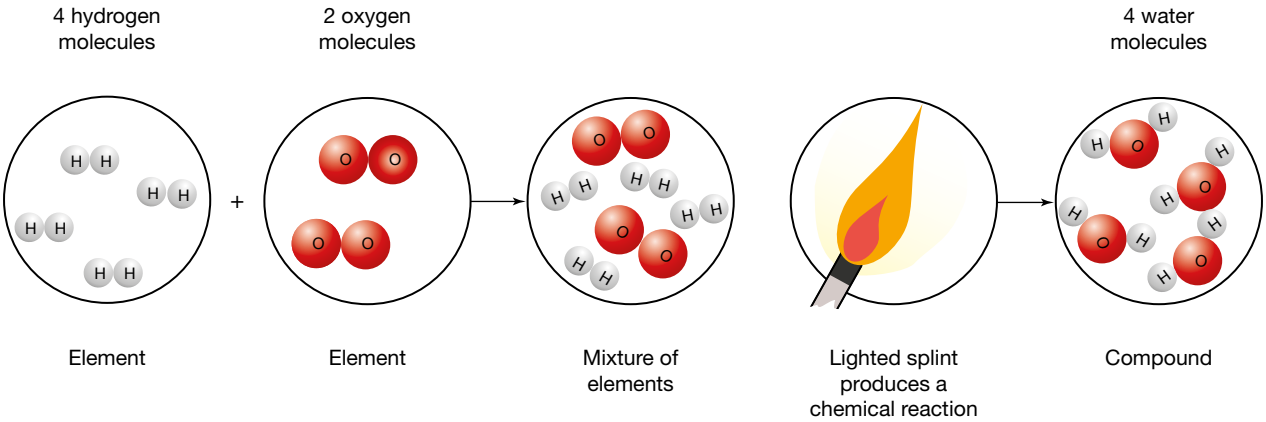

FIGURE 5.5 The chemcical reaction between oxygen and hydrogen

on Resources

eWorkbooks	Topic 5 eWorkbook (ewbk-4788) Starter activity (ewbk-4790) Student learning matrix (ewbk-4792)
Practical investigation eLogbook	Topic 5 Practical investigation eLogbook (elog-0554)
learnon	Access and answer an online Pre-test and receive **immediate corrective feedback** and **fully worked solutions** for all questions.

5.2 Chemical formulae and equations

LEARNING INTENTION

At the end of this subtopic you will be able to write balanced chemical equations using chemical formulae.

5.2.1 Chemical equations

In order to communicate with each other easily about chemical reactions, scientists all over the world need to use the same language. The language used by scientists in chemistry involves chemical symbols, formulae and **equations**.

Word equations provide a simple way to describe chemical reactions by stating the reactants and products. Chemical equations that use formulae provide more information. They show how the atoms in the reactants combine to form the products.

Writing chemical equations involves some simple mathematics and a knowledge of chemical formulae. Chemical equations are set out in the same way as word equations, with the reactants to the left of the arrow and products to the right. However, they are different from word equations in three ways:

- Formulae are used to represent the chemicals involved.
- The physical states of the chemicals are often included.
- Numbers are written in front of the formulae in order to balance the numbers of atoms on each side of the equation.

equation statement describing a chemical reaction, with the reactants on the left and the products on the right separated by an arrow

Some common formulae for different compounds are listed in tables 5.1 and 5.2.

TABLE 5.1 The formulae of some common ionic compounds

Compound	Formula
Sodium hydroxide	$NaOH$
Sodium chloride	$NaCl$
Sodium sulfate	Na_2SO_4
Sodium citrate	$C_6H_5O_7Na_3$
Sodium hydrogen carbonate	$NaHCO_3$
Copper(II) hydroxide	$Cu(OH)_2$
Copper(II) sulfate	$CuSO_4$
Magnesium chloride	$MgCl_2$
Mercury(II) oxide	HgO

TABLE 5.2 The formulae of some common covalent compounds

Compound	Formula
Water	H_2O
Citric acid	$C_6H_8O_7$
Carbon dioxide	CO_2
Oxygen	O_2
Hydrochloric acid	HCl
Carbon monoxide	CO
Hydrogen	H_2
Methane	CH_4
Ammonia	NH_3

The steps used in balancing equations are described below.

Balancing equations

Step 1: Determine the reactants and products and write a word equation

The products of a reaction must be known from either observation or reliable sources (such as chemists). For example, it is well known that the product of the reaction between hydrogen gas and oxygen gas is water vapour (gas.) Use the knowledge of the reactants and products to write a word equation.

$$\text{hydrogen} + \text{oxygen} \longrightarrow \text{water}$$

Step 2: Chemical formulae

You need to know the formulae of all the reactants and products. For example, the:

- formula of hydrogen gas is H_2
- formula of oxygen gas is O_2
- formula of water vapour is H_2O.

Remember! Because each substance has only one correct chemical formula, it **cannot** be changed by altering the subscript numbers.

Step 3: Write down the equation

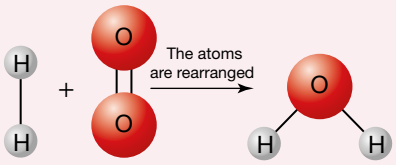

FIGURE 5.6 Reactants and products

The formulae must be written according to the word equation, with reactants on the left side of the arrow and products on the right side.

$$H_2 + O_2 \longrightarrow H_2O$$

Step 4: Balance the numbers of atoms

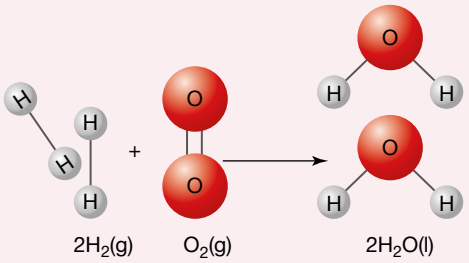

FIGURE 5.7 Checking reactants and products balance

First, make a list of the elements present in the formulae under the heading 'Element', as shown in the following table. Then count up how many atoms of each element are represented by the formulae under the headings 'Reactants' and 'Products'.

Element	Reactants	Products
H	2	2
O	2	1

You can see that there are not enough oxygen atoms on the product side. The only way this can be adjusted is by writing numbers in front of the chemical formulae.

When we write a number **in front** of a formula, it **multiplies all the atoms** in that formula. Let's increase the number of oxygen atoms on the product side by placing a 2 in front of the formula for water.

$$H_2 + O_2 \longrightarrow 2\,H_2O$$

Recounting the atoms we find:

Element	Reactants	Products
H	2	4
O	2	2

The oxygen atoms are now balanced, but the hydrogen atoms are not. Let's try writing a 2 in front of hydrogen's formula on the reactant side to increase the number of hydrogen atoms.

$$2\,H_2 + O_2 \longrightarrow 2\,H_2O$$

Counting the atoms again we find:

Element	Reactants	Products
H	4	4
O	2	2

The numbers of each of the elements are the same on both sides of the equation. The equation is balanced!

Step 5: Include the states

To indicate the physical state of each chemical involved in the reaction, the following symbols are used:

- solid (s)
- liquid (l)
- aqueous (aq)
- gas (g).

Write the correct symbol representing the physical state of each reactant and product.

$$2\,H_2(g) + O_2(g) \longrightarrow 2\,H_2O(l)$$

The chemical equation is complete.

CASE STUDY: Another example of balancing a chemical equation

When methane gas burns in air, carbon dioxide and water are produced.

Step 1: Determine the reactants and products and write a word equation

The reactants are methane and oxygen and the products are carbon dioxide and water.

As a word equation, this is:

methane gas + oxygen gas ⟶ carbon dioxide + water vapour

Step 2: Chemical formulae

Determine the formulae for each reactant and product:

- methane gas = CH_4
- oxygen gas = O_2
- carbon dioxide = CO_2
- water vapour = H_2O.

Step 3: Write down the equation

Replace the words in the word equation with the formulae:

$$CH_4 + O_2 \longrightarrow CO_2 + H_2O$$

Step 4: Balance the number of atoms

Count the number of atoms of each element for the reactants and products.

Element	Reactants	Products
C	1	1
H	4	2
O	2	3

If the number of atoms of each element is the same on both sides of the equation, the equation is already balanced. If not, numbers need to be placed in front of one or more of the formulae to balance the equation. These numbers are called coefficients and they multiply all of the atoms in the formula.

To balance the hydrogen atoms, put a 2 in front of H_2O:

$$CH_4 + O_2 \longrightarrow CO_2 + 2H_2O$$

The oxygen atoms can be balanced by putting a 2 in front of the O2 on the left:

$$CH_4 + 2O_2 \longrightarrow CO_2 + 2H_2O$$

The equation is now balanced. It can be checked by counting the number of atoms of each element on both sides of the new equation.

Element	Reactants	Products
C	1	1
H	4	4
O	4	4

Step 5: Include the states

Include the states for each. Ensure that you include water as a gas, because the question specifies water vapour is produced.

$$CH_4 + 2O_2(g) \longrightarrow CO_2(g) + 2H_2O(g)$$

ACTIVITY: Modelling equations

Use a molecular modelling kit to model the equation showing the reaction between oxygen and hydrogen. Start with two oxygen atoms joined to make an oxygen molecule and two lots of two hydrogen atoms. Rearrange these to make two water molecules.

on Resources

eWorkbooks	Chemical equations (ewbk-4793)
	Balancing chemical equations (ewbk-4795)
	A world of reactions (ewbk-4797)
Interactivity	Balancing chemical equations (int-0677)
assesson	Additional automatically marked question sets

5.2 Exercise

learnon

To answer questions online and to receive **immediate feedback** and **sample responses** for every question, go to your learnON title at www.jacplus.com.au.

Select your pathway

LEVEL 1	LEVEL 2	LEVEL 3
Questions	Questions	Questions
1, 2, 5	3, 6, 9	4, 7, 8

Remember and understand

1. MC In what way/s are word equations different from equations in which chemical formulae are used?
   - A. Word equations do not have the formulae of the chemicals involved.
   - B. Word equations always include the states of the reactants and products.
   - C. Numbers are used in word equations, so it is possible to know the numbers of atoms involved.
   - D. All of the above.
2. MC How are the states (solid, liquid and gas) indicated in a chemical equation?
   - A. The states are not indicated in a chemical equation.
   - B. The symbols (s) for solid, (l) for liquid and (g) for gas are placed after each reactant and product.
   - C. The symbols (1) for solid, (2) for liquid and (3) for gas are placed before each reactant and product.
   - D. The symbols (s) for solid, (l) for liquid and (g) for gas are placed before each reactant and product.
3. MC What is an aqueous solution?
   - A. A substance that has melted and formed a liquid
   - B. A substance that has been dissolved in hydrochloric acid
   - C. A substance that has been dissolved in water
   - D. A substance in the form of gas
4. Explain why it is necessary to balance chemical equations.

Apply and analyse

5. Match each metal given in the following table with its chemical symbol

Metal	Symbols
a. Sodium	A. Cu
b. Mercury	B. Na
c. Magnesium	C. Mg
d. Copper	D. Hg

6. Write a word equation and a balanced chemical equation with the states for the following.
   a. When carbon monoxide gas and oxygen gas react to form carbon dioxide gas.
   b. When sodium hydroxide solution and hydrochloric acid solution react to form sodium chloride solution and water.
7. Write a balanced equation using formulae for the reaction that occurs when you eat a sherbet lolly. These sweets commonly contain citric acid $C_6H_8O_7$(aq) and sodium hydrogen carbonate $NaHCO_3$(aq). In the mouth, these chemicals dissolve in your saliva and react together to form sodium citrate solution, carbon dioxide gas and water.

Evaluate and create

8. Write a chemical equation with the states for the following.
   a. When mercury metal and oxygen gas react to form solid mercury(II) oxide.
   b. When magnesium metal and hydrochloric acid solution react to form hydrogen gas and magnesium chloride solution.
   c. When sodium metal and water react to form hydrogen gas and sodium hydroxide solution.
   d. When copper(II) sulfate solution and sodium hydroxide solution react to form solid copper(II) hydroxide and sodium sulfate solution.
   e. When iron metal reacts with oxygen gas to produce solid iron(II) oxide.
9. Create an instructional flowchart explaining how to balance a chemical equation. Use an example that has not already been covered in this subtopic to show this process.

Fully worked solutions and sample responses are available in your digital formats.

5.3 Precipitation reactions

LEARNING INTENTION

At the end of this subtopic you will be able to describe precipitation reactions and predict what substance will form a precipitate using the rules of solubility.

5.3.1 Aqueous solutions

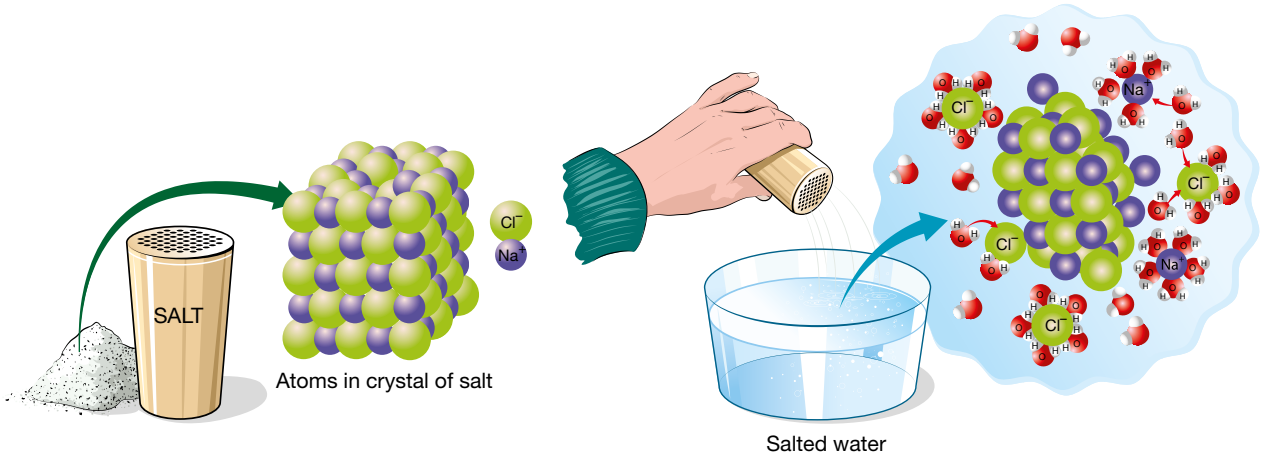

When table salt (sodium chloride) is dissolved in water to form an **aqueous solution**, it seems to disappear. The ions in the salt no longer bond together as a large array of positive and negative ions like they do as a solid. The sodium ions and the chloride ions separate when they dissolve (see figure 5.8).

aqueous solution solution in which water is the solvent

FIGURE 5.8 Sodium chloride dissolving in water. In water, oxygen has a slight negative charge and hydrogen has a slight positive charge. Therefore, the chloride ions are attracted to the positively charged hydrogen and the sodium ions are attrached to the negatively charged oxygen.

Sodium chloride dissolving in water can be represented by the following equation:

$$NaCl(s) \xrightarrow{H_2O} Na^+(aq) + Cl^-(aq)$$

Ions in aqueous solutions are, therefore, separate entities and are able to react independently.

Ionic compounds dissolve in water to varying degrees. Some are soluble, others slightly soluble and others insoluble. Substances that are soluble will dissolve. Substances that are not soluble will form a precipitate.

ionic compounds compounds containing positive and negative ions held together by the electrostatic force

Rules of solubility

1. All compounds containing either the Na^+, NO_3^-, NH_4^+ or K^+ ion will dissolve in water. Compounds containing these ions never form precipitates. (This is sometimes known as the **SNAP** rule: an acronym for **s**odium ion, **n**itrate ion, **a**mmonium ion and **p**otassium ion.)
   Example: NaCl, NH_4Cl, K_2SO_4 and $AgNO_3$ are all soluble in water and therefore do not form precipitates.
2. Compounds containing the Cl^-, Br^- and I^- ions are soluble, except when they contain the Ag^+, Pb^{2+} or Hg^{2+} ions.
   Example: $FeCl_3$, $ZnBr_2$ and AlI_3 are soluble, but that AgCl, $HgBr_2$ and PbI_2 are not soluble and will form a precipitate.
3. Compounds containing the SO_4^{2-} ion are soluble, except for $BaSO_4$, $PbSO_4$ and $CaSO_4$.
   Example: $ZnSO_4$ is soluble, but $BaSO_4$ is not soluble and will form a precipitate.
4. Compounds containing OH^-, CO_3^{2-} and PO_4^{3-} are insoluble except when they contain the ions Na^+, NH_4^+ or K^+.
   Example: $BaCO_3$ and $Zn(OH)_2$ will form insoluble precipitates, but Na_2CO_3 and KOH will not.
5. Some compounds are slightly soluble. These include $Ca(OH)_2$, $PbCl_2$, $PbBr_2$, $CaSO_4$ and Ag_2SO_4.

5.3.2 Precipitates

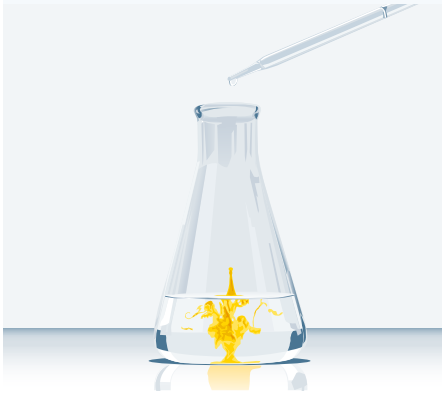

FIGURE 5.9 The formation of the brilliant yellow precipitate, lead iodide, from the colourless solutions of lead nitrate and potassium iodide

When two solutions containing dissolved ions are mixed together, the ions are able to come into contact with each other. Oppositely charged ions attract. In some cases, the attraction is strong enough to form ionic bonds and hence a new ionic compound. Some of these compounds are insoluble (unable to dissolve in water) and so a solid called a **precipitate** forms. Chemical reactions in which precipitates form are called **precipitation reactions**. When colourless lead nitrate solution and colourless potassium iodide solution are added together, a brilliant yellow precipitate is formed, as shown in figure 5.9.

on Resources

Video eLesson Precipitation (eles-2058)

Changing partners

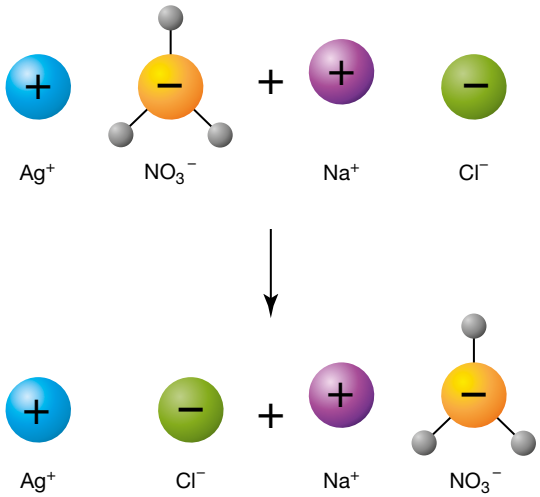

FIGURE 5.10 Ions can change partners when a chemical reaction takes place.

Another example of a precipitation reaction occurs between silver nitrate solution and sodium chloride solution (see figure 5.10). When these two colourless solutions are added together in a test tube, the contents become cloudy, indicating that a precipitate has formed. If the tube is allowed to stand for a while, the solid settles to the bottom and we can see that a clear solution is also present. The products of the reaction are insoluble solid silver chloride (the precipitate) and sodium nitrate (not visible because it is soluble in water).

Silver nitrate, sodium chloride and sodium nitrate all dissolve in water. Therefore, they have the symbol (aq). Silver chloride does not dissolve in water, so it has the symbol (s) to indicate that it is solid.

This precipitation reaction can be represented by the following equation:

silver nitrate + sodium chloride ⟶ silver chloride + sodium nitrate

$$AgNO_3(aq) + NaCl(aq) \longrightarrow AgCl(s) + NaNO_3(aq)$$

The equation shows that the ions in the reactants have changed partners. The silver ion is paired with the chloride ion on the product side of the reaction and the sodium ion is paired with the nitrate ion. The opposite is the case on the reactant side. A positive ion can pair up only with a negative ion because oppositely charged ions are attracted to each other. When writing the formula of any new compound, the positive ion is always written first.

precipitate solid product of a chemical reaction that is insoluble in water

precipitation reaction chemical reaction in which there is a water insoluble product

elog-0556

INVESTIGATION 5.1

Will it precipitate?

Aim

To predict and test for precipitation when a variety of solutions are added to each other

Materials

- 5 semi-micro test tubes and a test-tube rack
- a white tile and a black tile
- safety glasses, a laboratory coat and gloves
- dropping bottles of the following solutions: copper sulfate, sodium chloride, silver nitrate, cobalt chloride, sodium hydroxide, potassium iodide

Method

1. For each combination of solution, predict if a precipitate will form.
2. Place 10 drops of copper sulfate solution in each test tube.
3. Predict which of the tubes will form a precipitate, record your predictions.
4. Add 10 drops of sodium chloride to the first test tube, 10 drops of silver nitrate to the second, and so on until each tube contains copper sulfate solution and one other solution.
5. Hold a black or white tile behind the test tube if necessary, to detect the presence of a precipitate. Record your results.
6. Tip the residues into a waste bottle. Wash out the test tubes thoroughly and this time place 10 drops of sodium chloride in each of the test tubes. Again, add one of the other solutions to each test tube (but not copper sulfate, which has already been tested). Record your results.
7. Repeat until all possible pairs of solutions have been tested.

CAUTION

Wear safety glasses, a laboratory coat and gloves.

Results

Record your observations in a table similar to the following. For each combination, place a cross if no precipitate appears or a tick if a precipitate appears. If a precipitate appears, note its colour.

TABLE The precipitation of combinations of aqueous solutions

	Copper sulfate	Sodium chloride	Silver nitrate	Cobalt chloride	Sodium hydroxide	Potassium iodide
Copper sulfate						
Sodium chloride						
Silver nitrate						
Cobalt chloride						
Sodium hydroxide						
Potassium iodide						

Discussion

1. Write word equations for each of the pairs that reacted to form a precipitate.
2. Use formulae to write chemical equations for each of the pairs that reacted to form a precipitate. You will need to balance some of the equations.
3. Check to see if the rules for solubility match your results.

Conclusion

Write a conclusion for this investigation, linking back to the aim of the investigation.

Conservation of mass

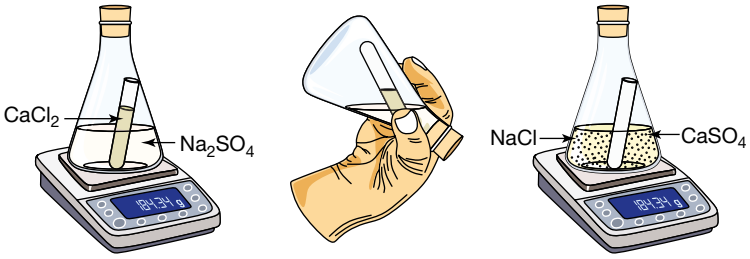

FIGURE 5.11 The reaction between sodium sulfate and calcium chloride follows the Law of Conservation of Mass.

Regardless of how substances within a closed system are changed, the total mass remains the same.

Figure 5.11 shows the reaction between sodium sulfate and calcium chloride. Not only does a precipitate form during the reaction but, as the diagram shows, the mass of the products also equals the mass of the reactants, so mass is conserved.

$$CaCl_2 + Na_2SO_4 \longrightarrow CaSO_4 + 2NaCl$$

Reactants = 184.34 g

Products = 184.34 g

Reactants mass (g) = Products mass (g)

$CaCl_2$	Calcium chloride solution
Na_2SO_4	Sodium sulfate solution
$CaSO_4$	Calcium sulfate white precipitate
NaCl	Sodium chloride solution

Resources

eWorkbook	Precipitation (ewbk-4799)
Video eLesson	Priestley and the Law of Conservation of Mass (eles-1767)
assesson	Additional automatically marked questions sets

5.3 Exercise

learnon

To answer questions online and to receive **immediate feedback** and **sample responses** for every question, go to your learnON title at www.jacplus.com.au.

Select your pathway

LEVEL 1	LEVEL 2	LEVEL 3
Questions 1, 3	Questions 2, 4, 5	Questions 6, 7

Remember and understand

1.

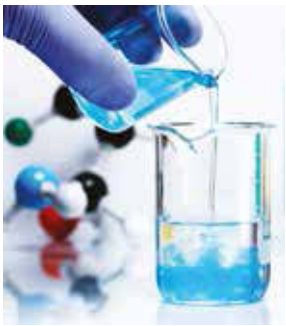

MC What is a precipitate?
   - A. A substance that is soluble in water.
   - B. An insoluble solid that can form when two aqueous ionic solutions react together.
   - C. A solution in which water is the solvent.
   - D. The product of a chemical reaction.

2.

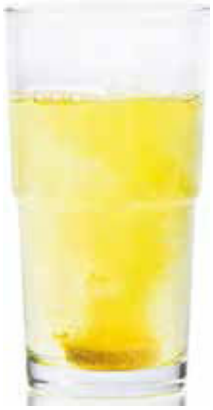

MC Which of the following is the correct equation for the reaction that occurs when the salt copper sulfate dissolves in water?
   A. $Cu^{2+}(s) + SO_4^{2-}(s) \longrightarrow CuSO_4(aq)$
   B. $CuSO_4(s) \longrightarrow Cu^{2+}(aq) + SO_4^{2-}(aq)$
   C. $CuSO_4(s) \longrightarrow Cu^{2+}(l) + SO_4^{2-}(l)$
   D. $CuSO_4(s) \longrightarrow Cu^{2+}(s) + SO_4^{2-}(s)$

3. **MC** Which of the following compounds will be insoluble in water? Select all possible answers from the options provided.
   A. $CuCO_3$
   B. AgI
   C. NaCl
   D. $Mg(OH)_2$

Apply and analyse

4. Describe the expected observations if potassium iodide (KI) and sodium carbonate (Na_2CO_3) are mixed together.
5. **SIS** Use the rules of solubility in section 5.3.1 to complete the following table.

TABLE Showing solubilities of compounds

Compound	Soluble	Slightly soluble	Insoluble
a. Sodium hydroxide			
b. Calcium sulfate			
c. Iron(II) carbonate			
d. Silver chloride			
e. Zinc phosphate			

Evaluate and create

6.

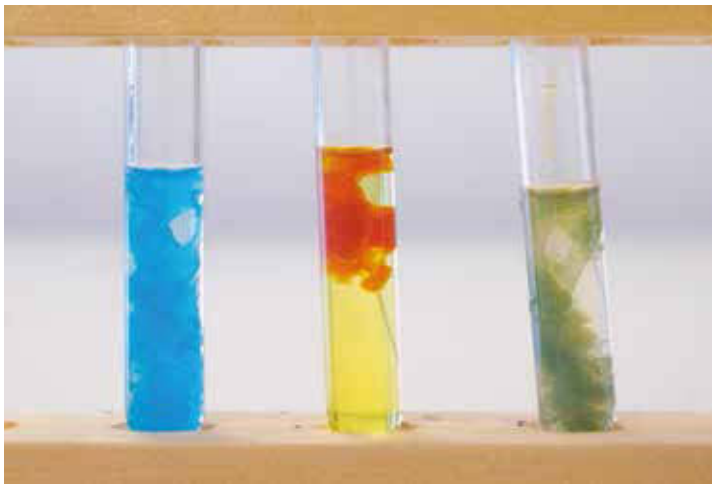

SIS The following image shows the results of three precipitation reactions.

   Test tube A contains a precipitate of copper(II) hydroxide, the precipitate in test tube B is iron(III) hydroxide and the precipitate in test tube C is iron(II) hydroxide.
   For each of the precipitates, write the equation for a reaction that could have formed them. (*Hint:* use the rules of solubility given in section 5.3.1.)
7. **SIS** A student wishes to confirm the solubility rules for compounds containing the OH^- group. Design an investigation a student would conduct to explore this. Ensure you outline any health and safety requirements. You may wish to research different substances to investigate.

Fully worked solutions and sample responses are available in your digital formats.

5.4 Dangerous goods and hazardous substances

LEARNING INTENTION

At the end of this subtopic you will be able to explain the difference between dangerous goods and hazardous substances and be able to create and understand risk assessments and safety data sheets.

5.4.1 Chemicals can be a health hazard

Many of the chemicals used in industry, medicine, schools, universities and homes can be hazardous to your health. The hazards come about because these chemicals can react with parts of your body — inside or out. Apart from the dangers to your own health, chemicals can react with common substances such as water and air or have properties that cause great damage to property and the environment.

Laws exist, at both national and state level, to ensure that people who use harmful chemicals are informed about how to handle them safely. For this purpose, harmful chemicals are placed within one or both of the **dangerous goods** or **hazardous substances** groups.

5.4.2 Dangerous goods

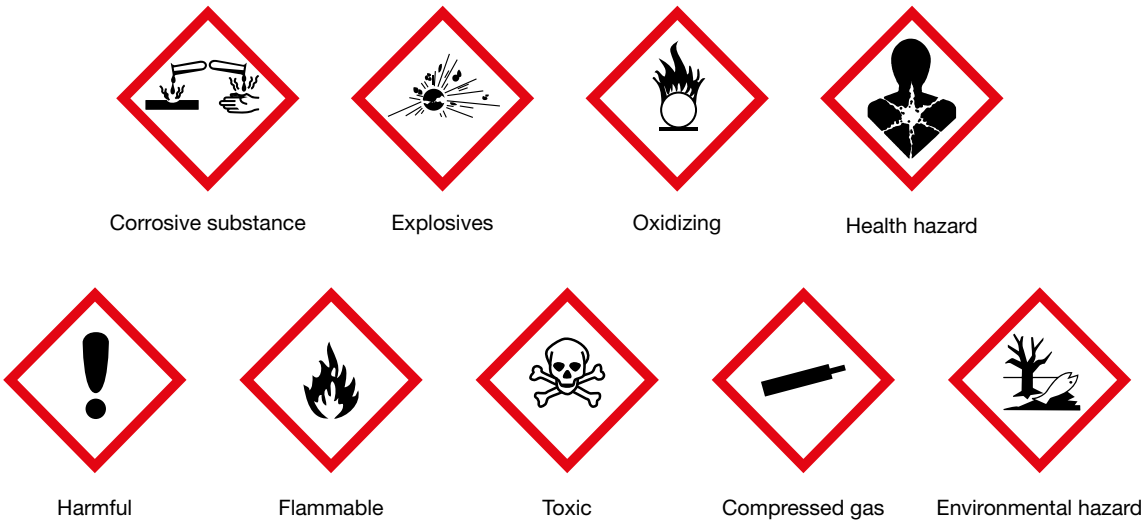

FIGURE 5.12 The nine GHS pictograms

Chemicals in the dangerous goods group are those that could be dangerous to people, property or the environment. Most dangerous goods are grouped into one of nine classes according to the greatest immediate risk they present. The nine classes are often represented using GHS (Globally Harmonized System) hazard pictograms. These hazard pictograms are shown in figure 5.12. Dangerous goods must be identified with the appropriate dangerous goods sign on their labels.

Outside these nine classes, there are two other groups of dangerous goods.

1. Goods too dangerous to be transported.
2. Combustible liquids (C1), which includes liquids that are not as easily ignited as flammable liquids, but which will ignite at temperatures below their boiling point.

Additionally, symbols are also used if chemicals are being transported. Table 5.3 lists the classes and subclasses, along with their respective label signs, for chemicals being transported.

dangerous goods chemicals that could be dangerous to people, property or the environment

hazardous substances chemicals that have an effect on human health

TABLE 5.3 Classes and subclasses of dangerous goods being transported

Class	Description	Sign
Class 1	Explosive substances or articles used to produce explosions	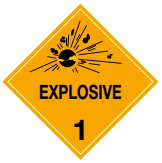
Class 2.1	Flammable gases: gases that ignite in air if in contact with a source of ignition such as a spark or flame	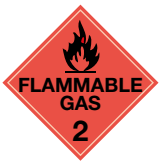
Class 2.2	Non-flammable, non-toxic gases: these gases may cause suffocation	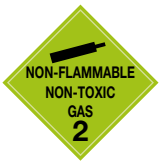
Class 2.3	Toxic gases: gases likely to cause death, serious illness or injury if inhaled	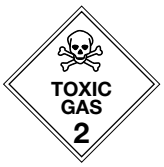
Class 3	Flammable liquids: liquids with vapours that can ignite on contact with air at temperatures below 60.5 °C	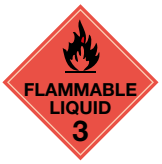
Class 4.1	Flammable solids: solids that are easily ignited by a source of ignition such as a spark or flame	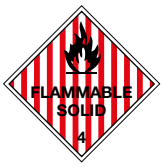
Class 4.2	Substances liable to spontaneous combustion: solids that can ignite without an external source of ignition	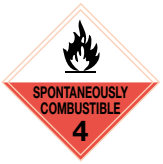
Class 4.3	Substances that emit flammable or toxic gases on contact with water	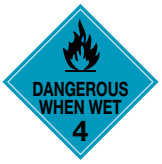
Class 5.1	Oxidising agents: substances that may contribute to the combustion of other substances, increasing the risk of fire	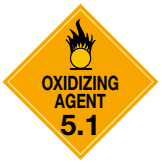

(continued)

TABLE 5.3 Classes and subclasses of dangerous goods being transported *(continued)*

Class	Description	Sign
Class 5.2	Organic peroxides: substances that undergo exothermic decomposition reactions	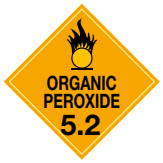
Class 6.1	Toxic substances: chemicals likely to cause death, serious illness or injury if swallowed, inhaled or brought into contact with skin	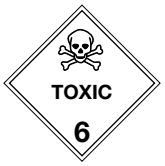
Class 6.2	Infectious substances: substances containing micro-organisms likely to cause diseases in humans or animals	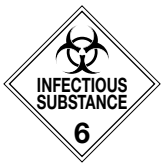
Class 7	Radioactive material	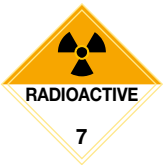
Class 8	Corrosive substances: substances that corrode metals or cause injury by reacting on contact with living tissue	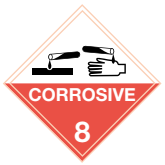
Class 9	Miscellaneous dangerous goods and articles: dangerous substances and objects that do not belong to the other classes	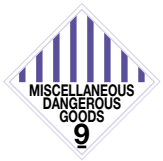

5.4.3 Hazardous substances

Chemicals in the hazardous substances group are those that have an effect on human health. The effect may be immediate, such as poisoning and burning, or long term, such as causing liver disease or cancer. Hazardous substances can enter the body in a number of ways. They can be inhaled, absorbed through the skin, ingested (swallowed) or injected.

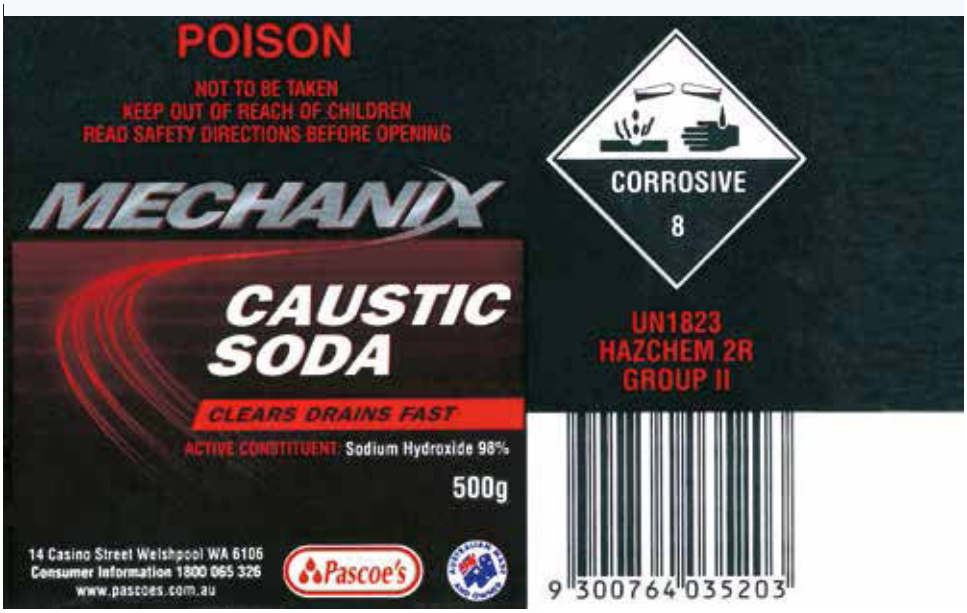

FIGURE 5.13 A hazardous substance label

Hazardous substances are identified on their labels by a signal word (or words) providing a warning about the substance, or the word 'Hazardous' printed in red. Signal words include 'dangerous poison', 'poison', 'warning' and 'caution'. Labels of hazardous substances also include:

- information about the risks of the substance
- directions for use
- safety information
- first aid instructions and emergency procedures.

If the substance is also in the dangerous goods group, the label will include the appropriate diamond sign showing its class.

5.4.4 Safety data sheets

All employers are required by law to make sure that their employees are fully informed about the chemicals in the workplace that are classified as dangerous goods and/or hazardous substances. A list of such chemicals stored or used in the workplace must be kept, along with a copy of each chemical's **safety data sheet (SDS)**. Chemical suppliers are required to provide an SDS for each of the hazardous substances or dangerous goods they supply. In turn, employers are required to make the SDS accessible to employees who are exposed to the chemicals.

An SDS is likely to consist of several A4 pages. Many of them can be downloaded directly from the internet or through a manufacturer. The information on an SDS should include:

- the ingredients of the product
- the date of issue — an up-to-date SDS should be no more than five years old
- information about health hazards and first aid instructions
- precautions that need to be taken when using the product
- information about safe storage and handling of the product.

Assessing risk

A **risk assessment** identifies the potential hazards of an experiment and gives protective measures to minimise the risk. Before any experiment involving chemicals is conducted in your school laboratory, a risk assessment is carried out. The form of a risk assessment varies from school to school, but will always contain:

- a summary of the experiment
- a list of the risks and safety precautions for each chemical
- information about whether the chemical is classified as a hazardous substance or dangerous good
- a list of protective measures to be taken. These might include the use of a fume hood and/or the wearing of safety glasses or other protective items.
- first aid information

Most of the information used in a risk assessment is obtained from the SDS for each chemical used. The date on the SDS used for each chemical must be stated to ensure that the risk assessment is up to date.

Part of a risk assessment sheet is shown in figure 5.14. Risk assessment sheets in schools are usually completed and signed by a qualified science teacher or laboratory technician. Your science teacher is required to carefully read the risk assessment sheet before allowing an experiment involving chemicals to commence.

safety data sheet (SDS) document containing important information about hazardous chemicals

risk assessment document outlining potential hazards of an experiment and providing protective measures to minimise risk

FIGURE 5.14 Part of a risk assessment sheet for Investigation 4.5

RISK ASSESSMENT SHEET

ACTIVITY	Investigating reactivity	
REFERENCE	Science Quest 10	
	TOPIC 4: Chemical patterns	INVESTIGATION 4.5

SUMMARY OF EXPERIMENT
INVESTIGATING REACTIVITY
1. Place pieces of magnesium, copper, zinc, aluminium and iron in test tubes.
2. Add 1 mol L^{-1} hydrochloric acid to the test tubes and observe the reaction.

PROTECTIVE MEASURES				
GLASSES	**GLOVES**	**DUST MASK**	**LAB COAT**	**FUME HOOD**
x			x	x

SAFETY INFORMATION

REACTANT	
Hydrochloric acid 1 mol L^{-1}	
Hazards	Safety precautions
• **Low toxicity; not classified as a hazardous chemical**	• **Do not breathe gas/fumes/vapour/spray.** • **Wear suitable protective clothing.** • **Avoid contact with skin.**

FIRST AID	
SWALLOWED	Contact doctor or poisons centre. Give glass of water.
EYE	Wash with running water for 15 minutes. Seek medical attention.
SKIN	Remove contaminated clothing. Wash with soap and water.
INHALED	Fresh air. Rest. Keep warm.

REACTANT	
Magnesium	
Hazards	Safety precautions
• **Highly flammable in contact with water** • **Can cause violent reactions with ethanol, salts, sulfur, phosphorus and silica** • **Burns with a bright white light which can damage eyes**	• **Wear suitable clothing and eye protection.** • **Do not breathe dust.** • **Never add water to this product.** • **Keep locked up.** • **Avoid contact with skin.**

FIRST AID	
SWALLOWED	Rinse mouth with water.
EYE	Wash with running water.
SKIN	Wash with soap and water. For burns: immerse in cold running water. Bandage lightly. Seek medical attention.
INHALED	Blow nose. Rinse mouth with water.

on Resources

eWorkbook	Understanding chemical hazards (ewbk-4801)
Video eLesson	Saving acid wetlands (eles-1072)
Interactivities	Hazardous substances (int-5891) The components of a risk assessment (int-8099)
Weblinks	RiskAssess for Schools WorkSafe
assesson	Additional automatically marked question sets

5.4 Exercise

learnON

To answer questions online and to receive **immediate feedback** and **sample responses** for every question, go to your learnON title at www.jacplus.com.au.

Select your pathway

LEVEL 1	LEVEL 2	LEVEL 3
Questions	Questions	Questions
1, 2, 3, 6	5, 7, 9, 10	4, 8, 11, 12

Remember and understand

1. MC Dangerous goods are chemicals that could be dangerous to what?
   - A. People
   - B. Property
   - C. The environment
   - D. All of the above
2. MC If a chemical in the dangerous goods group is explosive, toxic and corrosive, how is the decision about which class it is placed in made?
   - A. It is placed in the class based on the greatest immediate threat that the chemical presents.
   - B. It is placed in all three classes.
   - C. It will be placed in the flammable class.
   - D. It will be placed in the toxic class.
3. Describe what the chemicals listed as hazardous substances have in common.
4. Outline two similarities and two differences between the transport pictograms and the GHS pictograms.
5. SIS Explain the difference between the purposes of an SDS and a risk assessment.

Apply and analyse

6. Explain the purpose of safety data sheet in a laboratory.
7. Explain how you will know if a person in a laboratory has read the SDSs for hazardous substances and dangerous goods.
8. Identify four individuals whose responsibility is it to make sure that people have access to a SDS for each of the hazardous chemicals and dangerous goods that they store or use.
9. Explain the difference between flammable liquids (Dangerous goods, Class 3) and combustible liquids (Dangerous goods, C1).

Evaluate and create

10. SIS Explain why water may be considered a health hazard in a laboratory.
11. Many chemical suppliers provide access to SDSs online. Use the internet to search for an SDS on hydrochloric acid and use it to answer the following questions.
    - a. What are some alternative names for hydrochloric acid?
    - b. What are the health hazards of hydrochloric acid?
    - c. What first aid treatment is recommended if hydrochloric acid:
      - i. is ingested (swallowed)?
      - ii. makes contact with an eye?
    - d. What recommendations are made for the storage of hydrochloric acid?
12. SIS A student wishes to conduct an investigation in which they explore the colour a Bunsen burner flame turns under the presence of barium chloride, copper chloride and sodium chloride. Write a clear risk assessment for this investigation, exploring the chemicals and equipment used.

Fully worked solutions and sample responses are available in your digital formats.

5.5 Types of chemical reactions

LEARNING INTENTION

At the end of this subtopic you will be able to describe the different types of chemical reactions such as corrosion, displacement, decomposition, combination, photochromic and redox reactions.

5.5.1 Classifying chemical reactions

In a world where countless chemical reactions take place, it is helpful to classify the reactions. They can be classified according to whether they release or absorb energy. They can also be grouped according to the nature of the reactants, the nature of the products, the way in which charged particles in atoms rearrange themselves, or even the number of reactants. Any one reaction can fall into several different groups.

5.5.2 Redox reactions

In many chemical reactions, electrons are either completely or partially moved from one atom, ion or molecule to another. This process is known as **electron transfer**. Chemical reactions that involve electron transfer are called **redox reactions**. Redox reactions are extremely important in industry and in our everyday lives.

A redox reaction is really two reactions occurring simultaneously. In the electron transfer process, one reactant loses electrons and another gains electrons. Loss of electrons is known as **oxidation**. Gain of electrons is called **reduction**. Oxidation and reduction always occur together, thus the two words are combined to form the word *redox*, which is used to describe reactions where electrons are transferred.

Each of the corrosion, displacement, combustion and combination reactions described below are examples of redox reactions. Oxidation and reduction can be clearly seen in the reaction when zinc corrodes.

electron transfer movement of electrons from one atom, ion or molecule to another

redox reaction chemical reaction involving oxidation and reduction; that is, electron transfer

oxidation chemical reaction involving the loss of electrons by a substance

reduction chemical reaction involving the gain of electrons by a substance

The mnemonic **OIL RIG** may help you to remember these processes: oxidation is loss of electrons, reduction is gain of electrons.

EXTENSION: The early days of oxidation

In the early days of chemistry, oxidation was defined as the combination of a chemical with oxygen or as the removal of hydrogen from a compound. Reduction was defined as the opposite of oxidation; that is, the removal of oxygen or the combination of hydrogen with a chemical. Today, we know that oxygen and hydrogen are not necessarily involved at all in a redox reaction. An example is when sodium metal and chlorine gas are produced by passing an electric current through molten sodium chloride.

Sodium ions + chloride ions ⟶ sodium metal + chloride gas

$$2Na^+(l) + 2Cl^-(l) \longrightarrow 2Na(s) + Cl_2(g)$$

In this redox reaction, sodium is reduced because it gains electrons, and chlorine is oxidised.

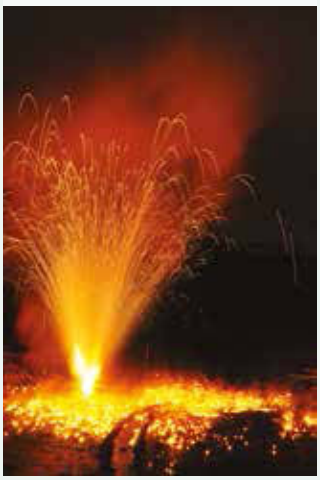

FIGURE 5.15 Sodium metal exploding on water

Oxidation is now defined as the transfer of electrons from a reactant. In the redox reaction included here, chlorine is oxidised and sodium is reduced. However, when sodium metal is produced, it is extremely reactive and will explode on contact with air or water as shown in figure 5.15.

on Resources

Video eLesson Sodium metal reacts with liquid (eles-2717)

5.5.3 Corrosion

Corrosion is a chemical reaction in which a metal is 'eaten away' by substances in the air or water. The tarnishing of silver jewellery and cutlery, rust (see figure 5.16), and the green coating that appears on copper are all examples of corrosion. Corrosion is an oxidation reaction usually involving oxygen.

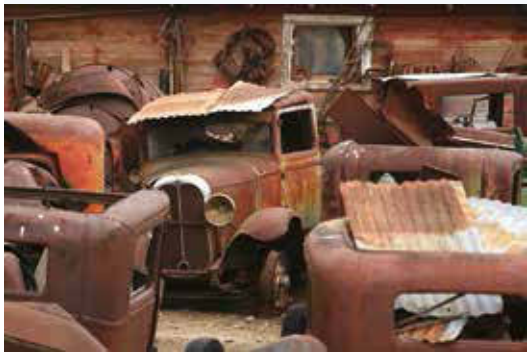

FIGURE 5.16 The rusting of these old car wrecks is an example of corrosion.

Rust protection

If you look at a sheet of **galvanised** iron, you will notice that it does not have a shiny metallic surface. Galvanised iron has been coated with a layer of zinc metal. The zinc prevents the iron underneath from reacting with oxygen and water in the air and rusting. Instead, the zinc corrodes first.

Corrosion of zinc

1. In the corrosion of the layer of zinc used to protect iron from rusting, a transfer of electrons from the zinc atoms to the oxygen molecules occurs. This causes the formation of positive zinc ions and negative oxide ions. This is the redox process, which happens in the presence of water.

$$\underset{\text{Zinc atoms}}{2Zn(s)} + \underset{\text{Oxygen molecules}}{O_2(g)} \longrightarrow \underset{\text{Zinc ions}}{2Zn^{2+}(aq)} + \underset{\text{Oxygen ions}}{O^{2-}(aq)}$$

   In this reaction, zinc atoms lose electrons, so zinc is oxidised. Oxygen molecules gain electrons, so oxygen is reduced. Remember that oxidation and reduction always occur together.
2. These oppositely charged ions attract and bond together to form the ionic compound zinc oxide. In this reaction, zinc atoms lose electrons, so zinc is oxidised. Oxygen molecules gain electrons, so oxygen is reduced. Remember that oxidation and reduction always occur together.

$$\underset{\text{Zinc ions}}{2Zn^{2+}(aq)} + \underset{\text{Oxygen ions}}{2O^{2-}(aq)} \longrightarrow \underset{\text{Zinc oxide Compound}}{2ZnO(s)}$$

5.5.4 Displacement reactions

In the classroom laboratory, waste solutions containing silver ions are never poured down the sink. They are collected and sent to commercial laboratories where the valuable silver is recovered from the solutions. Silver metal can be recovered from silver nitrate solution simply by adding a piece of copper wire.

Reactions of this type, where an element displaces another element from a compound, are called **displacement reactions**. In this example, copper has displaced the silver from the silver nitrate solution. The reactions of metals with acids are examples of displacement reactions.

corrosion chemical reactions that wear away a metal

galvanised describes a metal coated with a more reactive metal that will corrode first, preventing metal from corroding

displacement reactions chemical reactions in which a less reactive element in a reactant is replaced by a more reactive element

The chemical equation for the displacement of the silver ion from silver nitrate by copper is:

copper + silver nitrate ⟶ silver + copper nitrate

$$Cu(s) + 2AgNO_3(aq) \longrightarrow 2Ag(s) + Cu(NO_3)_2(aq)$$

In this reaction, electrons are transferred from the copper atoms to the silver ions. Silver ions (Ag^+) in the solution gain electrons to form atoms of solid silver. Thus, silver ions are reduced. Copper atoms (Cu) lose electrons, forming copper ions (Cu^{2+}), which dissolve into a solution. The formation of copper ions changes the colour of the solution from colourless to blue. The copper atoms are oxidised. The nitrate ion is not involved in the electron transfer.

on Resources

Video eLesson Displacement reaction between copper wire and silver (eles-2714)

5.5.5 Combustion – a burning question

Combustion reactions are those in which a substance reacts with oxygen, and heat is released. Examples of combustion reactions include the burning of petrol in a motorcycle engine, wax vapour in a candle flame and natural gas in a kitchen stove. In each of these cases, **hydrocarbons** (compounds containing only the elements carbon and hydrogen) combine with oxygen in the air to form carbon dioxide gas and water vapour. This is shown in the following equation for the combustion of methane (natural gas) in a gas jet.

The chemical equation for the combustion of methane is:

$$\underset{\text{methane}}{CH_4(g)} + \underset{\text{oxygen}}{2O_2(g)} \longrightarrow \underset{\text{carbon dioxoide}}{CO_2(g)} + \underset{\text{water}}{2H_2O(g)}$$

In this redox reaction, oxygen is added to the carbon atom in methane so oxygen is reduced and the carbon in methane is oxidised.

on Resources

Video eLesson Burning a candle (eles-2715)

5.5.6 Decomposition

In **decomposition reactions** one single compound breaks down into two or more simpler chemicals. An example of this is the decomposition of zinc carbonate. This is represented by the equation:

$$ZnCO_3(s) \longrightarrow ZnO(s) + CO_2(g)$$

combustion reactions chemical reaction in which a substance reacts with oxygen and heat is released

hydrocarbons compounds containing only carbon and hydrogen

decomposition reactions chemical reactions in which one single compound breaks down into two or more simpler chemicals

elog-0558

INVESTIGATION 5.2

Decomposing zinc carbonate

Aim

To observe a decomposition reaction

Materials

- laboratory coat and safety glasses
- zinc carbonate powder
- spatula
- Bunsen burner, heatproof mat and matches
- large Pyrex test tube and test-tube rack
- test tube holder
- electronic balance
- marking pen
- stereo microscope
- Petri dish

Method

1. Place two spatulas of zinc carbonate powder in the test tube. Weigh the test tube and record the mass.
2. Mark the level of the powder in the test tube with the marking pen.
3. Heat the test tube gently in a blue Bunsen burner flame for 5 to 10 minutes.
4. While heating the test tube, hold a lit match at the mouth of the tube. Record your observations.
5. Allow the test tube to cool down. Note any change in the level of powder and then reweigh the test tube. Record the mass.
6. Place small amounts of zinc carbonate and the powder from the test tube in the Petri dish. Examine them using a stereo microscope. Record your observations.

CAUTION

Wear safety glasses and a laboratory coat. Make sure the test tube is not pointing at anyone.

Results

Record your observations, and ensure you note down any recorded masses.

Discussion

1. Which gas was given off during the reaction?
2. Explain any change that occurred in the mass.
3. Write word and formula equations for the reaction.
4. Explain why a lighted match is held over the test tube.
5. Suggest how this experiment test could be improved.

Conclusion

Write a conclusion for this investigation, linking back to the aim.

5.5.7 Combination reactions

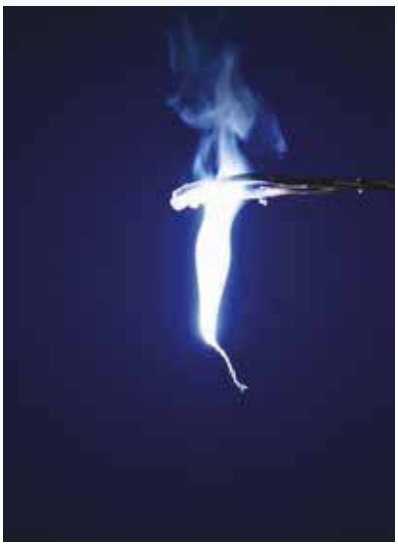

FIGURE 5.17 Magnesium ribbon burning in air with a brilliant white light.

Often two elements combine in chemical reactions to form a compound. Such reactions are called **combination reactions**. The reaction of magnesium with oxygen is a spectacular example. Magnesium burns in air, producing a brilliant flash of white light, as shown in the figure 5.17.

The chemical equation describing the combination of magnesium and oxygen as a result of burning is:

$$2Mg(s) + O_2(g) \longrightarrow 2MgO(s)$$

In this reaction, electrons are transferred from the atoms in the magnesium metal to the oxygen atoms in the oxygen molecule. This forms positive metal ions and negative oxide ions. These ions are attracted to each other because of their opposite charges and form the white ionic solid magnesium oxide. Magnesium, which loses electrons, is oxidised, and oxygen is reduced.

Notice that this combination reaction is also a combustion reaction. It is also an exothermic reaction because it transfers energy to the surroundings. (Endothermic reactions are chemical reactions that absorb energy from the surroundings.)

combination reactions chemical reaction in which two substances, usually elements, combine to form a compound

on Resources

Video eLesson Magnesium burning (eles-2716)

5.5.8 Photochromic reactions

People who wear glasses often don't want to swap over to sunglasses when they go outside. **Photochromic** lenses solve the problem by darkening as the wearer moves from indoors into bright sunshine (see figure 5.18). They lighten again when the wearer moves back into an area of low light. Plastic photochromic glasses use organic material that darkens the lenses when exposed to ultraviolet light.

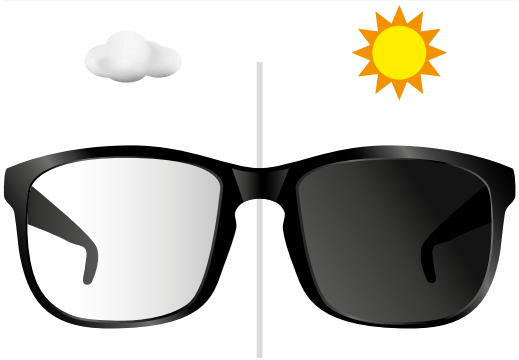

FIGURE 5.18 Photochromic lenses darken in bright sunshine and lighten in areas of low light.

Glass photochromic glasses work due to the presence of silver chloride (AgCl) crystals in the glass. When in sunshine, ultraviolet light is absorbed by the silver chloride crystals and a redox reaction occurs. Electrons are transferred from the chloride ions to the silver ions according to the equation:

$$Ag+ + Cl^- \longrightarrow Ag + Cl$$

Silver particles then form in the glass, darkening the lens so that visible light is absorbed and reflected.

The fading of the dark glass is more complicated. The chlorine atoms are very reactive. To stop them reacting with the silver atoms and reversing the process too quickly, singly charged copper ions are dissolved in the molten glass during the manufacturing process. These ions react with the chlorine atoms to form chloride ions and doubly charged copper ions in the reaction:

$$Cu^+ + Cl \longrightarrow Cu^{2+} + Cl^-$$

When the glasses are no longer in the sunlight, the doubly charged copper ions accept an electron from the silver atom. The silver ion re-forms and the dark lens becomes light again.

$$Cu^{2+} + Ag \longrightarrow Cu^+ + Ag^+$$

5.5.9 Synthesis of pharmaceuticals

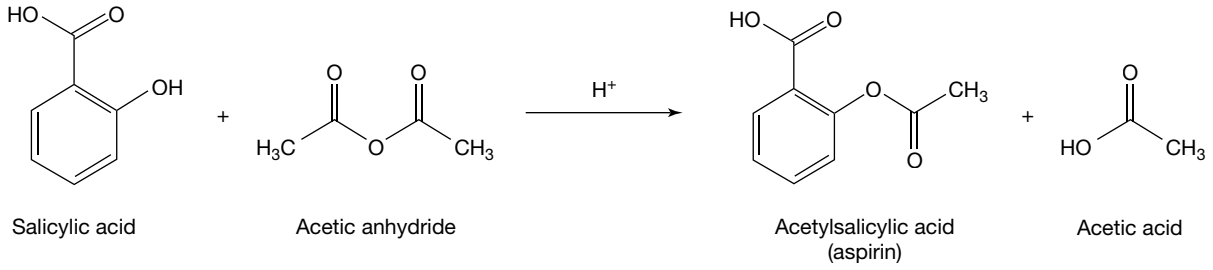

FIGURE 5.19 The chemical equation for the formation of aspirin

Aspirin is one of the most widely known pharmaceuticals in the world. It was created from a reaction between salicylic acid, found naturally in the bark of some willow trees, and acetic anhydride. The chemical reaction is shown in figure 5.19.

photochromic describes lenses made from glass that darkens in bright light

Unfortunately, some people experience problems when taking aspirin, so a more effective and easily digested pharmaceutical was developed called ibuprofen. This has a similar chemical structure to aspirin and can be used in a similar way. Many pharmaceuticals are developed in this way.

CASE STUDY: Aspirin

The chemical equation for the formation of aspirin is shown in figure 5.19. The hexagonal structure is called a *benzene ring*, which is a cyclical hydrocarbon containing six carbon atoms bonded together in a ring with six hydrogen atoms attached. The reaction is a type of substitution reaction, where one species is substituted for another.

on Resources

eWorkbooks	Metal displacement (ewbk-4803) Corrosion and combustion (ewbk-4805)
Interactivity	Time Out: 'Reactions' (int-0759)
assesson	Additional automatically marked question sets

5.5 Exercise

learnon

To answer questions online and to receive **immediate feedback** and **sample responses** for every question, go to your learnON title at www.jacplus.com.au.

Select your pathway

LEVEL 1	LEVEL 2	LEVEL 3
Questions 1, 2, 3, 5	Questions 4, 8, 9, 10	Questions 6, 7, 11, 12

Remember and understand

1. Complete the following table to summarise each of the groups of reactions discussed in this subtopic.

TABLE Descriptions and examples of different reaction types

Reaction type	Description	Example
a. Corrosion		
b. Displacement	When an element displaces another element to form a compound	
c.		Reaction between petrol and oxygen in a car engine
d.	When a compound breaks down into two or more simpler substances	
e. Combination		
f.	Reactions that involve the transfer of electrons	Darkening

2. Explain what all redox reactions have in common.
3. MC When does oxidation occur?
   A. Electrons are 'gained', or transferred to an atom or ion
   B. Electrons are 'lost', or transferred away from an atom or ion
   C. Electrons are 'gained' or 'lost' from an atom or ion
   D. One single compound breaks down into two or more simpler chemicals
4. Outline the difference between a redox and a decomposition reaction.
5. Explain the meaning of the word *redox*.

Apply and analyse

6. Consider the reaction:

$$2Zn(s) + O_2(g) \longrightarrow 2ZnO(s)$$

   State from which reactant are the electrons being transferred.
7. Photochromic glasses work due to the presence of silver chloride crystals in the glass. Explain how the glasses darken in bright sunshine and lighten in areas of low light.
8. a. Consider the following reaction:

copper metal + zinc sulfate solution ⟶ zinc metal + copper sulfate solution

      i. Write a balanced equation using formulae for the reaction.
      ii. What type of reaction is this?
   b. Consider the following reaction:

Sodium metal + oxygen gas ⟶ solid sodium oxide

      i. Write a balanced equation using formulae for the reaction.
      ii. What type of reaction is this?
   c. Consider the following reaction:

Carbon monoxide gas + oxygen gas ⟶ carbon dioxide gas

      i. Write a balanced equation using formulae for the reaction.
      ii. What type of reaction is this?
   d. Consider the following reaction:
      Hydrogen peroxide solution breaks down to form hydrogen gas and oxygen gas
      i. Write a balanced equation using formulae for the reaction.
      ii. What type of reaction is this?
9.

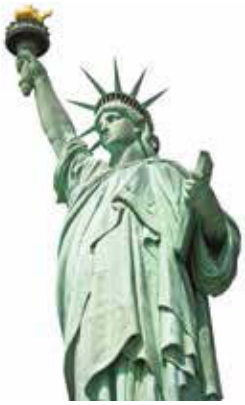

The Statue of Liberty is a famous landmark with an iconic blue-green colour. However, it wasn't always this colour. When the statue was unveiled in 1886, it was a shiny brown colour, like a penny. Explain why the statue looks blue-green now.

Evaluate and create

10. Aluminium is more reactive than iron; however, most aircrafts are made of aluminium. Research and explain why it doesn't degrade due to oxidation.
11. SIS An iron nail can be placed into a solution of copper sulfate.
    a. Design an experiment that would allow the results of this reaction to be determined.
    b. Research the expected results and show these using a chemical formula.
12. SIS Research a pharmaceutical, other than aspirin, and outline its synthesis. Include diagrams or create a model as part of your response.

Fully worked solutions and sample responses are available in your digital formats.

5.6 Batteries and electrolysis

LEARNING INTENTION

At the end of this subtopic you will be able to explain the working of batteries and the process of electrolysis in the extraction of metals.

5.6.1 Batteries

The chemical reactions that produce electrical energy in **electric cells** (more commonly known as batteries) are redox reactions.

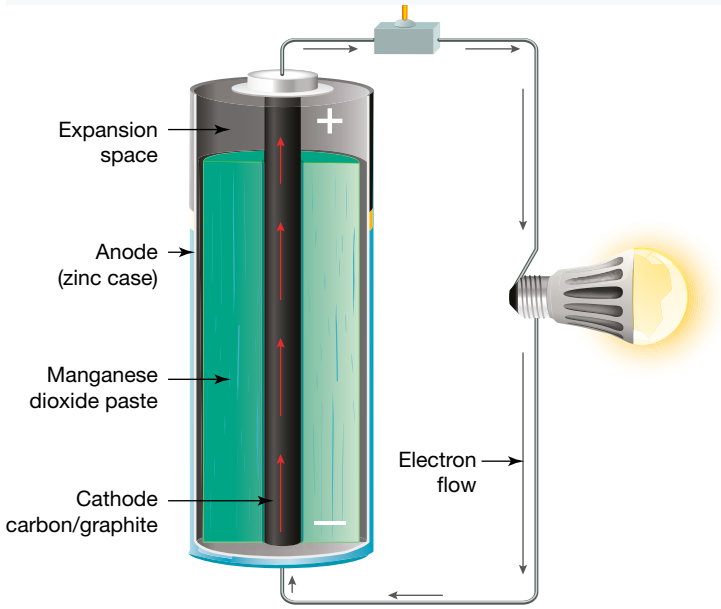

FIGURE 5.20 The electron flow in a dry cell battery

In electric cells, electrons are transferred from one reactant to another through the wires that make up the electric circuit. This is very useful because the moving electrons can provide the energy to operate our appliances. Chemical energy from the redox reaction is converted to electrical energy.

The reactants in the cells are not in direct contact with each other. In an ordinary carbon battery or dry cell, the reactants are separated by a paste that allows the movement of electric charge. The electrons flow from one reactant at the negative electrode, through the electric circuit to the other reactant at the positive electrode. Chemical products are formed at both electrodes.

electric cell battery where electrons are transferred from one reactant to another through the wires that make up the electric circuit

elog-0560

INVESTIGATION 5.3

Making a Daniell cell

Aim

To make a Daniell cell

Materials

- copper strip, 1 cm × 5 cm
- zinc strip, 1 cm × 5 cm
- 2 × 100 mL beakers
- 50 mL 1 mol L^{-1} zinc sulfate solution
- 50 mL 1 mol L^{-1} copper(II) sulfate solution
- strip of filter paper
- 0.5 mol L^{-1} potassium nitrate solution
- 2 connecting leads with alligator clips at one end and banana plugs at the other end
- galvanometer

Method

1. Pour 50 mL of copper sulfate solution into one beaker and 50 mL of zinc sulfate solution into the other beaker.
2. Soak the filter paper in potassium nitrate and form a 'bridge' between the two beakers using the filter paper, making sure that it is submerged in both copper(II) sulfate and zinc sulfate.
3. Place the zinc strip in the beaker containing zinc sulfate and the copper strip in the beaker containing copper(II) sulfate.
4. Connect the zinc and the copper with leads to a galvanometer. The zinc should be connected to the negative terminal and the copper should be connected to the positive terminal of the galvanometer.
5. Record your initial observations and the galvanometer reading. (You may also wish to wait and record the reading every 5 minutes for 20 minutes.)

Results

Record the reading (or readings) on the galvanometer.

Discussion

1. What evidence was there that a chemical reaction was taking place?
2. Was chemical energy transformed into electrical energy? How do you know?
3. What do you think would happen if you left the circuit connected overnight?

Conclusion

Write a conclusion for this investigation outlining your observations of the Daniell cell.

5.6.2 Extraction of metals through electrolysis

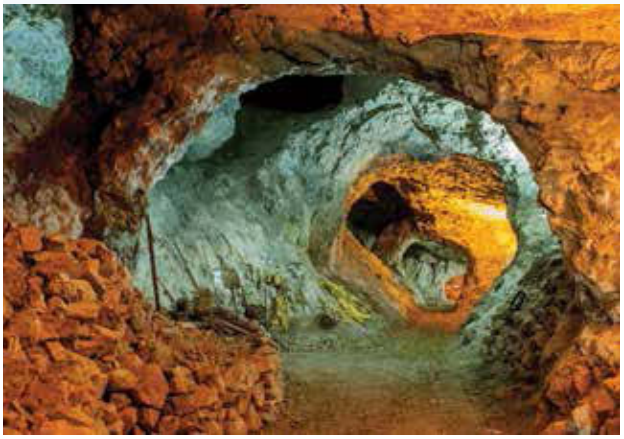

FIGURE 5.21 Mine for metal extraction

Metal extraction is the method used to extract metals from their ores depends on their reactivity. This always involves chemical reactions and often smelting, in which the mineral ore is melted. Smelting is used in the extraction of iron, copper and zinc ores.

The reactivity of a metal also influences how easily it is extracted. Silver and gold, for example, are unreactive and so are found naturally in their elemental state, which is why they have been known and used since ancient times. More reactive metals must be extracted from their ores. Ores are rocks that are mixtures of different compounds such as oxygen and carbon and from which it is economically viable to separate out the metal.

TABLE 5.4 Reactivity of metals and their extraction methods

Reactivity	Metal	Extraction
Unreactive	Silver, gold platinum	Found as free elements
Less reactive	Copper, mercury	Heating the metal ore in air
Reactive	Zinc, iron, tin, lead	Heating the metal ore with carbon
Very reactive	Aluminium, calcium, sodium, magnesium, potassium	Electrolysis of molten compound

Electrolysis

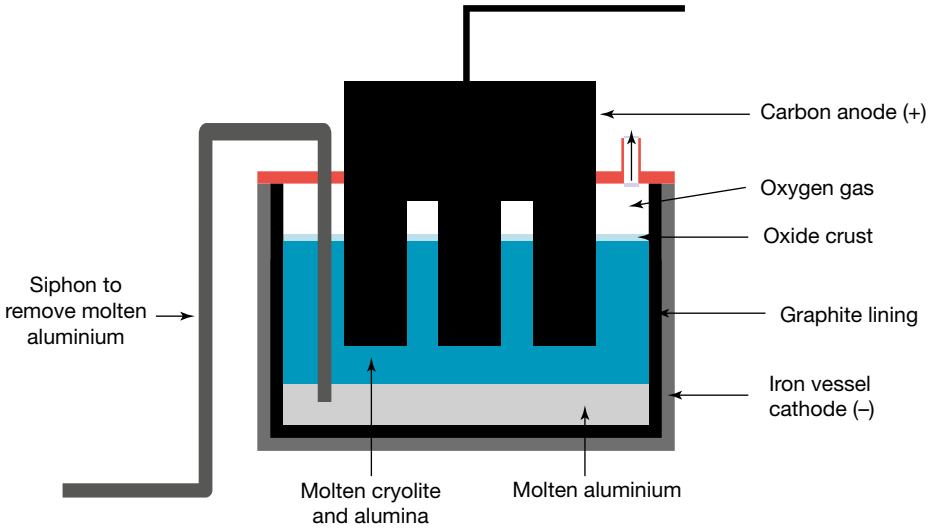

FIGURE 5.22 Extraction of aluminium using electrolysis

Extraction of aluminium from ore is achieved by **electrolysis** of molten aluminium ore. This involves passing an electric current through the molten ore. This is a very expensive process because of the amount of electrical energy needed. The high cost of aluminium extraction is one of the reasons that recycling of aluminium cans is so important.

The metal obtained from the extraction process still contains impurities. These are removed, leaving behind the pure metal. Copper and zinc are purified by electrolysis.

electrolysis passing an electric current through the molten ore or liquid

Electrode reactions:

At cathode: $4Al^{3+} + 12e^- \longrightarrow 4Al$

At anode: $6O^{2-} \longrightarrow 3O_2 + 12e^-$

Overall $4Al^{3+} + 6O^{2-} \longrightarrow 4Al + 3O_2$

EXTENSION: World's ten most precious metals

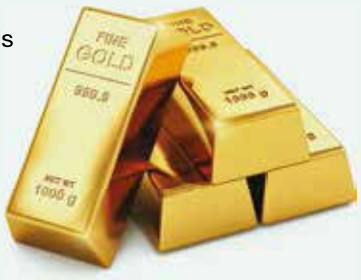

Rhodium (symbol Rh) is one of the rarest and most valuable precious metals. It is silvery white in colour and its major use is in the catalytic convertors in vehicles. In order, the world's most precious metals are:

1. rhodium
2. platinum
3. gold
4. ruthenium
5. iridium
6. osmium
7. palladium
8. rhenium
9. silver
10. indium.

on Resources

assesson Additional automatically marked question sets

5.6 Exercise

learnON

To answer questions online and to receive **immediate feedback** and **sample responses** for every question, go to your learnON title at www.jacplus.com.au.

Select your pathway

LEVEL 1	LEVEL 2	LEVEL 3
Questions	Questions	Questions
1, 2	3, 4, 6	5, 7

Remember and understand

1. MC What are the chemical reactions in batteries?
   A. Substitution reactions
   B. Redox reactions
   C. Combustion reactions
   D. Precipitation reactions
2. MC In electric cells, how are electrons transferred from one reactant to another?
   A. Through the wires that make up the electric circuit
   B. Through the casing of the battery
   C. Inside the battery
   D. Through the carbon rod
3. SIS Using table 5.4 in section 5.6.2, explain the trends seen in the reactivity of different metals.

Apply and analyse

4. Explain the process of electrolysis and give two examples where this process could be beneficial.
5. Using table 5.4 in section 5.6.2, explain how the most reactive elements are extracted from their ores.

Evaluate and create

6. Explain why the process of electrolysis involves passing an electric current through a liquid or molten substance.
7. SIS Research and describe how another metal is extracted and refined.

Fully worked solutions and sample responses are available in your digital formats.

5.7 Producing salts

LEARNING INTENTION

At the end of this subtopic you will be able to explain the neutralisation reaction and the production of salts.

5.7.1 Neutralisation reactions

Neutralisation is the name given to the chemical reaction in which an acid and a base react with each other to produce water. The other substance produced in a neutralisation reaction is called a **salt**. Many neutralisation reactions occur in water. These reactions are said to occur in 'solution'.

neutralisation reaction between an acid and a base

salt one of the products of the reaction between an acid and a base

Neutralisation reactions

metal hydroxide + acid ⟶ salt + water

metal oxide + acid ⟶ salt + water

metal carbonate + acid ⟶ salt + carbon dioxide + water

metal hydrogen carbonate + acid ⟶ salt + carbon dioxide + water

Your stomach contains hydrochloric acid, which helps to break up food for digestion. Too much acid, however, can be a problem. If your stomach produces too much acid, you may need to take an antacid such as milk of magnesia. This medicine has the solid base magnesium oxide (MgO) suspended in it. This base reacts with the hydrochloric acid in your stomach according to the equation:

$$\underset{\text{base}}{MgO(s)} + \underset{\text{acid}}{2HCl(aq)} \longrightarrow \underset{\text{salt}}{MgCl_2(aq)} + \underset{\text{water}}{H_2O(l)}$$

The products are the salt magnesium chloride and water. The salt contains the positive metal ion from the base and the negative non-metal ion from the acid.

The base sodium hydrogen carbonate, commonly known as bicarb, is a component of baking powder. It has the formula $NaHCO_3$ and contains the hydrogen carbonate ion HCO_3^-. When bases containing this ion react with acids, carbon dioxide gas is produced as well as salt and water. When hydrochloric acid and bicarb are mixed together, the following reaction takes place:

$$\underset{\text{base}}{NaHCO_3(s)} + \underset{\text{acid}}{HCl(aq)} \longrightarrow \underset{\text{salt}}{NaCl(aq)} + \underset{\text{carbon dioxide}}{CO_2(g)} + \underset{\text{water}}{H_2O(l)}$$

In both of the reactions mentioned, the salts formed were metal chlorides, because they contained the chloride ion (Cl^-) from the hydrochloric acid. Neutralisation reactions between many different acids and bases are possible; therefore, it is possible to produce many different salts. Some of these reactions are summarised in table 5.5.

TABLE 5.5 Some examples of neutralisation reactions

Base	Acid	Negative ion present in salt	Salt	Formula of salt
Sodium hydroxide	**Sulfuric** acid	Sulfate SO_4^{2-}	Sodium **sulfate**	Na_2SO_4
Magnesium oxide	Hydro**chloric** acid	Chloride Cl^-	Magnesium **chloride**	$MgCl_2$
Sodium oxide	**Acetic** acid	Acetate CH_3COO^-	Sodium **acetate**	CH_3COONa
Copper(II) oxide	**Nitric** acid	Nitrate NO_3^-	Copper(II) **nitrate**	$Cu(NO_3)_2$

CASE STUDY: Different types of salts

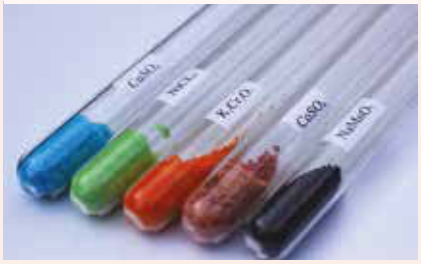

FIGURE 5.23 Many salts are brightly coloured.

Often when we hear the term *salt*, we automatically think of table salt (sodium chloride). However, sodium chloride is just one type of salt! Many salts are brightly coloured and can be highly poisonous.

Salts containing copper ions are usually blue, those containing nickel are pale green, those containing chromium can be green or orange, cobalt salts are pink, and manganese salts are usually black.

elog-0562

INVESTIGATION 5.4

Exploring neutralisation reactions

Aim

To identify the products of a reaction between an acid and a base

Materials

- safety glasses, gloves and laboratory coat
- 50 mL burette
- retort stand, bosshead and clamp
- tripod and gauze mat
- Bunsen burner, heatproof mat and matches
- 20 mL pipette
- 100 mL conical flask
- pipette bulb
- white tile
- dropping bottle of phenolphthalein indicator
- wire shaped into a loop with a handle
- small funnel
- 1 mol L^{-1} hydrochloric acid solution
- 1 mol L^{-1} sodium hydroxide solution
- evaporating dish
- silver nitrate solution in a dropping bottle
- sample of sodium chloride
- test tube

Method

1. Rinse the burette with the hydrochloric acid solution and then, using the funnel, fill the burette with the hydrochloric acid solution.
2. Rinse the pipette with sodium hydroxide solution using the pipette bulb.
3.

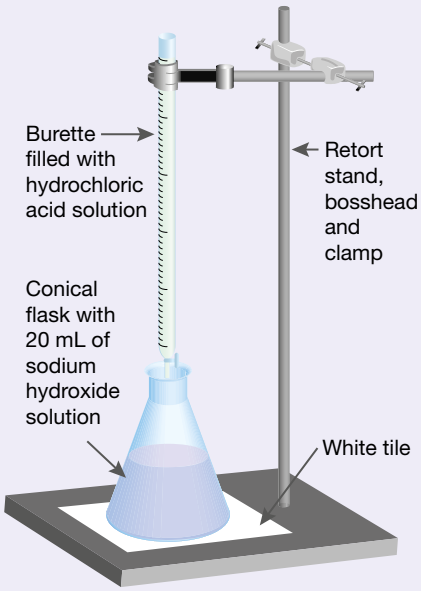

Set up the equipment as shown in the diagram. Use the pipette and bulb to transfer 20 mL of the sodium hydroxide solution into the conical flask.
4. Add a few drops of phenolphthalein indicator to the sodium hydroxide.
5. Add the acid from the burette carefully until the pink colour of the indicator disappears. The colour change indicates that the neutralisation reaction is complete.
6. Pour the contents of the flask into an evaporating dish. Heat the dish with the Bunsen burner and gently evaporate the water. Be careful — spattering may occur.
7. When the water has nearly evaporated, turn off the Bunsen burner and allow the dish to cool and the remaining water to evaporate without further heating.
8. Test the white crystals in the dish for the presence of sodium ions by placing a few crystals on a wire loop and heating in a Bunsen burner flame. Compare this flame colour with a known sample of sodium chloride.
9. Test for the presence of chloride ions by dissolving a few crystals in half a test tube of water and adding a few drops of silver nitrate solution. A white cloudiness indicates that chloride ions are present.

CAUTION

Wear safety glasses, gloves and a laboratory coat.

Results

Record your observations for this investigation.

Discussion

1. Write a word equation for the neutralisation reaction.
2. Write a balanced equation, using formulae, for the neutralisation reaction.
3. Design a test to show that water was the other product of the reaction.
4. Comment on the information that the flame and silver nitrate tests provided.
5. Which substance is the silver nitrate testing for?

Conclusion

Write a conclusion for this investigation, outlining your observations.

Resources

eWorkbooks Acids, bases and neutralisation (ewbk-4807)
Neutralisation and salts (ewbk-4809)

assessON Additional automatically marked question sets

5.7 Exercise

learnON

To answer questions online and to receive **immediate feedback** and **sample responses** for every question, go to your learnON title at www.jacplus.com.au.

Select your pathway

LEVEL 1	LEVEL 2	LEVEL 3
Questions	Questions	Questions
1, 4	2, 3, 5	6, 7

Remember and understand

1. MC What is a salt?
   A. An ionic compound
   B. The result of a reaction between an acid and a base
   C. The result of a reaction between a metal and an acid
   D. All of the above
2. Explain the main difference between the reaction of a metal oxide with an acid and a metal carbonate with an acid.

Apply and analyse

3. Write balanced chemical equations with the states for the following reactions. (Refer to subtopic 5.2 for chemical formulae.)
   a. Solid sodium hydrogen carbonate and sulfuric acid react to form a sodium sulfate solution, carbon dioxide and water.
   b. Solid potassium hydroxide and hydrochloric acid react to form a solution of potassium chloride and water.
   c. Solid copper oxide reacts with sulfuric acid to form a solution of copper sulfate and water.
4. Identify the name of the salt that forms from the following reactions. (Refer to table 5.5 to assist.)
   a. Magnesium hydroxide and hydrochloric acid
   b. Potassium hydroxide and acetic acid
   c. Sodium carbonate and sulfuric acid
5. Explain why an antacid is used for heartburn.

Evaluate and create

6. SIS You may have noticed some bare patches of soil under pine trees. This is due to the acidity in the soil. Research and explain how the acidity in the soil can be controlled.
7. SIS Universal indicator can be used to measure the pH of substances. Design an experiment that shows the change in pH during a neutralisation reaction. You may wish to research universal indicator and pH before you start.

Fully worked solutions and sample responses are available in your digital formats.

5.8 Fuels and hydrocarbons

LEARNING INTENTION

At the end of this subtopic you will be able to describe the formation, production and combustion of fossil fuels.

5.8.1 It begins with the Sun

The term **fossil fuels** refers to coal, natural gas and oil, all of which were formed from decaying plants or animals over tens or hundreds of millions of years.

The formation of fossil fuels begins with a chemical reaction called **photosynthesis**. This reaction requires energy from the Sun and a pigment in plants called **chlorophyll**.

Photosynthesis

Photosynthesis is described by the chemical equation below:

$$\underset{\text{carbon dioxide}}{6CO_2(g)} + \underset{\text{water}}{6H_2O(l)} \xrightarrow[\text{chlorophyll}]{\text{light energy}} \underset{\text{glucose}}{C_6H_{12}O_6(s)} + \underset{\text{oxygen}}{6O_2(g)}$$

Animals eat plants (or other animals that eat plants), so almost all energy in food consumed by animals begins with photosynthesis.

When animals and plants die, they decay and after millions of years form fossil fuels but the chemical energy stored within them remains in the fossil fuels. When fossil fuels are burnt, that chemical energy is converted to other forms of energy in combustion reactions (see subtopic 5.5).

fossil fuels substances such as coal, oil and natural gas that have formed from the remains of ancient organisms

photosynthesis food-making process in plants

chlorophyll the green-coloured chemical in plants that absorbs the light energy used in photosynthesis

5.8.2 Gas fuel

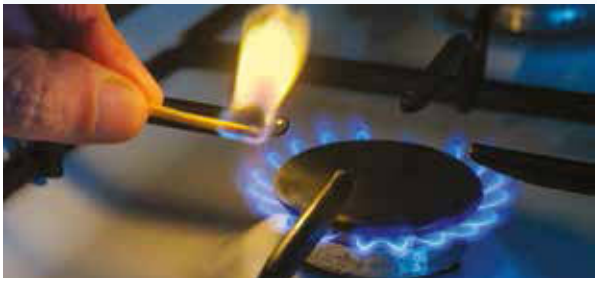

FIGURE 5.24 The flame burning on a gas stove is fuelled by methane

The flame you see on a gas stove results from the burning of natural gas. This gas was formed millions of years ago when the remains of tiny marine and freshwater plants and animals were transformed into natural gas that became trapped in rock. When natural gas is burned to heat water, your home or to cook food, methane reacts with oxygen to produce carbon dioxide and water vapour. During the reaction, the chemical energy stored in the methane molecules is transformed, heating the surrounding air, water or food.

The chemical equation describing the combustion of methane is:

methane + oxygen ⟶ carbon dioxide + water vapour

$$CH_4(g) + 2O_2(g) \longrightarrow CO_2(g) + 2H_2O(g)$$

5.8.3 Solid fuel

Another fuel that is formed over a period of millions of years is **coal**. Coal is formed from the remains of plants that were buried in sediments between 20 million and 300 million years ago. As coal (which consists mainly of carbon) is burned, it reacts with oxygen to produce carbon dioxide gas.

The chemical equation describing the combustion of coal is:

$$\text{carbon} + \text{oxygen} \longrightarrow \text{carbon dioxide} \quad C(s) + O_2(g) \longrightarrow CO_2(g)$$

In Australia, coal is used mainly in the generation of electricity. In power stations, the energy released in the chemical reaction is used to change water into steam. The rapidly moving steam turns turbines that generate electricity.

Coal is also used to make other fuels such as coal gas and to make methanol and coke. Coke is used in the refining of steel.

5.8.4 Liquid fuel

Crude oil is a sticky, dark, smelly liquid. Most of the chemicals in it are hydrocarbons — compounds of hydrogen and carbon atoms. Crude oil was formed from the remains of marine plants and animals that died over 200 million years ago.

Crude oil is a mixture of chemicals that includes diesel fuel, petrol, aviation fuel, tar, kerosene and many more hydrocarbons. So many chemicals make up crude oil that it has to be separated into the different hydrocarbons before it can be useful.

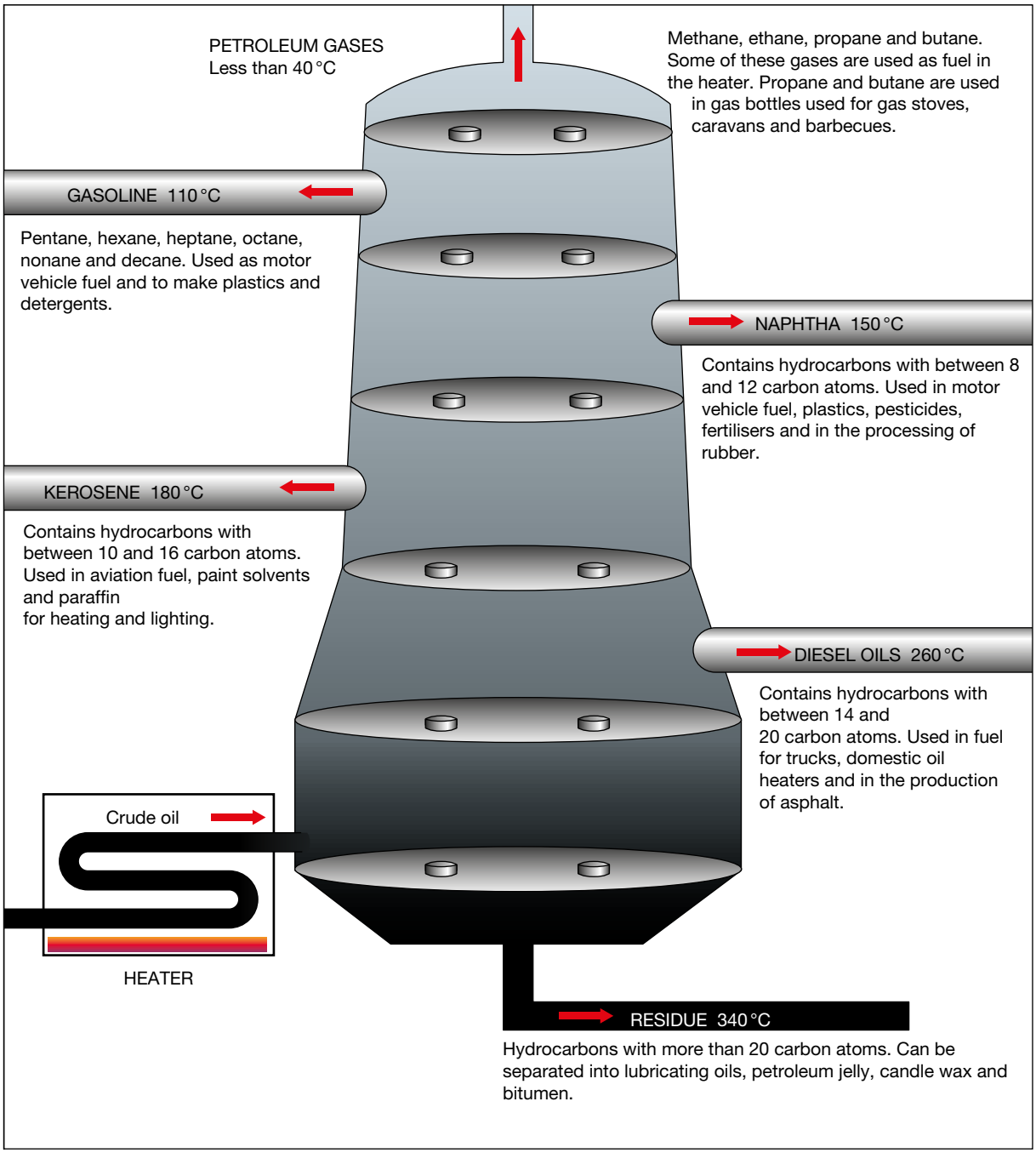

FIGURE 5.25 The fractional distillation of crude oil

Table 5.6 shows that the longer the molecule becomes, the higher its boiling point. Chemists use this property to separate the components of crude oil in a process called **fractional distillation**, as illustrated in figure 5.25.

coal a sedimentary rock formed from dead plants and animals that were buried before rotting completely

fractional distillation distillation of a mixture of substances with different boiling points

TABLE 5.6 The first ten hydrocarbons with single bonds and their boiling points

Hydrocarbon	No. of carbon atoms	Structure	Boiling point (°C)
Methane	1	CH_4	–164
Ethane	2	$CH_3–CH_3$	–89
Propane	3	$CH_3–CH_2–CH_3$	–42
Butane	4	$CH_3–CH_2–CH_2–CH_3$	0
Pentane	5	$CH_3–CH_2–CH_2–CH_2–CH_3$	36
Hexane	6	$CH_3–CH_2–CH_2–CH_2–CH_2–CH_3$	69
Heptane	7	$CH_3–CH_2–CH_2–CH_2–CH_2–CH_2–CH_3$	98
Octane	8	$CH_3–CH_2–CH_2–CH_2–CH_2–CH_2–CH_2–CH_3$	126
Nonane	9	$CH_3–CH_2–CH_2–CH_2–CH_2–CH_2–CH_2–CH_2–CH_3$	151
Decane	10	$CH_3–CH_2–CH_2–CH_2–CH_2–CH_2–CH_2–CH_2–CH_2–CH_3$	174

ACTIVTY: Building hydrocarbons

Use a molecular modelling kit to construct models of some of these hydrocarbons in table 5.6.

When crude oil is heated to 370 °C, most of its components are changed into a gaseous state. In fractional distillation, this gaseous crude oil is passed into the bottom of a fractionating tower, which becomes gradually cooler further up the tower. The hot vapours cool as they rise up the fractionating tower. The heaviest hydrocarbons condense back to a liquid near the base of the tower. The other hydrocarbons, still gases, rise through the tower until they cool off enough to condense back to a liquid (at a temperature just below their boiling point). The different hydrocarbons are separated at different places up the tower according to their different boiling points. Each **fraction** is piped away for processing. The longer the carbon chains, the more carbon to carbon bonds and so the more energy released by the hydrocarbon when it is combusted. Hence diesel fuels release more energy per molecule than gasoline fuels.

fraction part of a mixture

eles-4173

5.8.5 Alternatives to fossil fuels

The world's reserves of fossil fuels are limited, and eventually they will run out. At present, in Australia, we obtain roughly 80 per cent of our energy needs from fossil fuels. It is important that as well as conserving energy, we search for alternatives to fossil fuels. Trends over time in Australia have observed a decrease in the percentage of energy supplied by fossil fuels as we turn to renewable sources.

Biofuels

Biofuels are fuels made from **biomass**. Biomass is the name given to plant and animal tissue. Living things, including bacteria, animals and plants, are all energy converters. When they convert energy, some waste is produced. The chemical energy in waste and other chemicals made by living things can be converted into more useful forms of energy.

biofuels fuels manufactured from plant or animal material

biomass material produced by living organisms

biogas gas made from plant or animal waste

Biogas

Imagine producing fuel from human sewage! It would not only help solve the problem of disposing of human waste in big cities, but also reduce the demand for fossil fuels. You might be surprised to know that sewage is already being used to make fuel.

The fuel produced from biomass can be a solid (like the wood burned in an open fireplace or barbecue), a liquid (like ethanol) or a gas. The gas produced from biomass is known as **biogas**.

Plant and animal wastes can be converted to biogas in a biogas digester. Biogas is mainly methane and carbon dioxide. The methane produced can then be used for heating and to power homes and farms.

Biogas is the product of the chemical reaction that takes place when wastes rot in the absence of oxygen. The solids left over from the production of biogas can be used as fertiliser or combined with compost and sand to make organic soils.

Sewage treatment plants, and farms on which animals graze, are ideal locations for biogas digesters because of the availability of animal waste. Farms also provide a use for the leftover solids from biogas digesters.

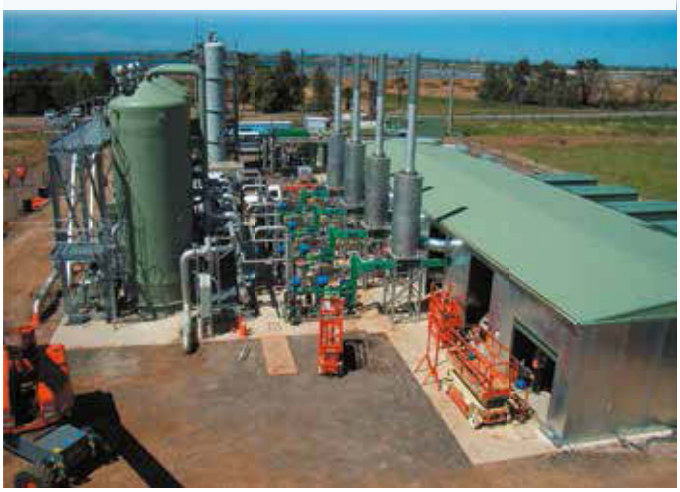

FIGURE 5.26 This biogas facility at Melbourne Water's Western Treatment Plant at Werribee is used to generate electricity.

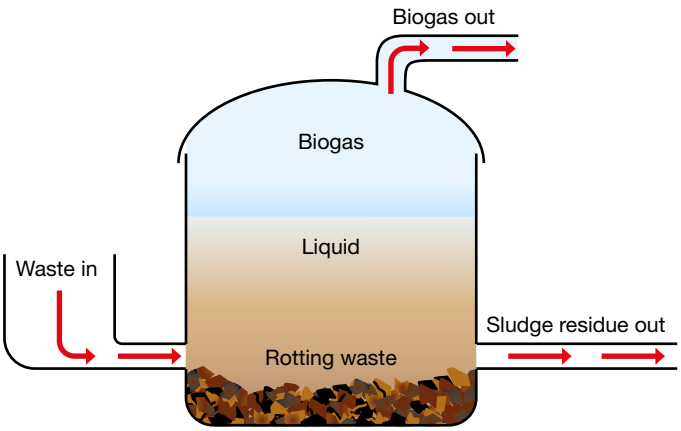

FIGURE 5.27 A simple household biogas digester

on Resources

Video eLesson Methane bubbles (eles-2718)

China leads the way

In China, where about 70 per cent of the population lives on farms or in villages, more than 12 million households use biogas digesters to provide energy for lighting and cooking. Human and animal waste is fed into the digester. Many digesters are directly connected to toilets and pigsties. The waste is allowed to rot, producing a gas that is about 60 per cent methane, which bubbles to the top of the digester. The dark and surprisingly odourless sludge residue is drained from the digester and used as fertiliser.

China also has more than 1500 larger biogas plants that produce gas for heating and the generation of electricity.

DISCUSSION

In groups, discuss and produce a report on each of the following questions.

a. Why should the use of biogas as a fuel for heating be encouraged?
b. Wood is an example of a biofuel. What are the disadvantages in the use of wood as a fuel?
c. Suggest a range of alternatives to fossil fuels that could be used to supply our energy needs in Australia. List the advantages and disadvantages of each alternative.

Alcohol — a petrol alternative

Alcohol produced from fermented sugar or corn is a biofuel that can be used to fuel motor vehicles. The alcohol produced from the **fermentation** of sugar is ethyl alcohol, commonly called **ethanol**. A chemical reaction called fermentation takes place in which the glucose is broken down to ethanol by the action of enzymes in the yeast.

fermentation a chemical process in which the glucose is broken down to ethanol by the action of yeast

ethanol the common drinking alcohol with molecules containing two carbon atoms

Fermentation of sugar

The fermentation of sugar is as follows:

$$\text{sugar} \xrightarrow{\text{yeast}} \text{ethanol} + \text{carbon dioxide}$$

$$C_6H_{12}O_6(aq) \xrightarrow{\text{yeast}} 2C_2H_5OH(aq) + 2CO_2(aq)$$

Ethanol as a fuel source has been most successfully adopted in Brazil, where there is a large source of sugar cane and conditions are suitable for fermenting and distilling the sugar cane. In Brazil, all passenger and light commercial vehicles are powered by ethanol or a blend of petrol and ethanol. New cars manufactured in Brazil are now designed to run on fuels that are made up of anything between 20 per cent and 100 per cent ethanol. They are known as 'flexible-fuel' or 'flex' vehicles.

Motor vehicles account for about two-thirds of the petroleum used in Australia. As reserves of petroleum become more scarce and expensive, ethanol is becoming a more desirable alternative. The use of biofuels like ethanol also helps to improve air quality and may reduce the production of greenhouse gases.

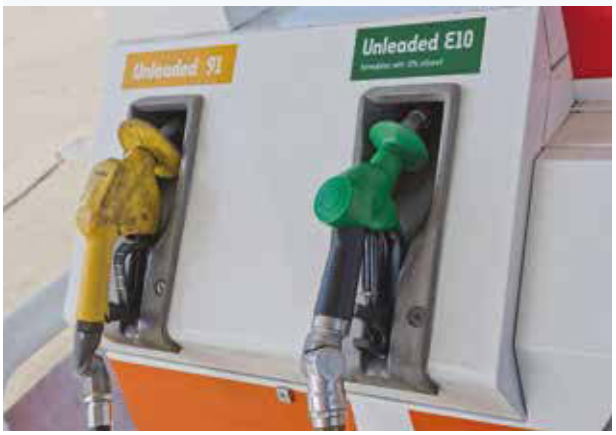

FIGURE 5.28 E10 is a blend of 10 per cent ethanol and 90 per cent unleaded petrol

A blend of ethanol and petrol is now available in Australia as E10, which is 10 per cent ethanol and 90 per cent unleaded petrol. Most new cars manufactured in Australia are able to run on E10.

DISCUSSION

When cows burp or pass wind, they release methane gas. In fact, cows are responsible for up to about 20 per cent of the methane in the atmosphere. Imagine if the methane could be used as fuel! Discuss the advantages and disadvantages this may pose.

on Resources

assesson Additional automatically marked question sets

5.8 Exercise

learnon

To answer questions online and to receive **immediate feedback** and **sample responses** for every question, go to your learnON title at www.jacplus.com.au.

Select your pathway

LEVEL 1	LEVEL 2	LEVEL 3
Questions	Questions	Questions
1, 2, 4, 7, 12	3, 5, 8, 9, 13	6, 10, 11, 14, 15

Remember and understand

1. MC Identify the type of chemical reaction in which fossil fuels are converted to other forms of energy.
   A. Combination
   B. Displacement
   C. Corrosion
   D. Combustion
2. MC What is the word equation for the burning of methane?
   A. Methane + oxygen $\longrightarrow$ carbon dioxide + water
   B. Methane + carbon dioxide $\longrightarrow$ oxygen + water
   C. Methane + water $\longrightarrow$ carbon dioxide + oxygen
   D. Methane + oxygen $\longrightarrow$ carbon dioxide + methane
3. Complete the following table, providing examples of how each crude oil can be used.

TABLE Different uses of crude oil

Crude oil	Use
a. Petroleum gas	
b. Gasoline	
c. Naphtha	
d. Kerosene	
e. Diesel	
f. Residue	

4. Explain the difference between biomass and biogas.
5. Explain what is meant by the term *fossil fuel* and why we need alternatives to fossil fuel.
6. Explain how alcohol produced from fermented sugar or corn is a biofuel that can be used to fuel motor vehicles.

Apply and analyse

7. Explain why fractional distillation is an important process.
8. Describe the process of producing biogas in a digester.
9. Explain why sites such as sewage treatment plants and farms on which animals graze are ideal locations for biogas digesters.
10. MC Which type of chemical reaction is used to produce ethanol by fermentation?
    A. Displacement reaction
    B. Corrosion reaction
    C. Combustion reaction
    D. Redox reaction
11. *'Fossil fuels can be referred to as stores of solar energy.'* Explain the meaning of this statement.

Evaluate and create

12. SIS Research the differences between kerosene and diesel oil. Summarise the differences they have, including in boiling points.
13. Which hydrocarbons release more energy per molecule, diesel oils or gasoline? Explain your answer.
14. SIS Use the information in table 5.6 of hydrocarbons to draw a graph showing the relationship between the number of carbon atoms in a hydrocarbon and the boiling point of the hydrocarbon. Explain how this relationship is useful in the refining of crude oil.
15. SIS Provide a summary of different types of fuels and explain which one is the most detrimental to the environment. Justify your response.

Fully worked solutions and sample responses are available in your digital formats.

5.9 Polymers

LEARNING INTENTION

At the end of this subtopic you will be able to explain the formation of polymers from monomers and the difference between thermoplastic and thermosetting polymers.

5.9.1 Plastics

Which material is strong, light in weight and cheap to make, comes in a huge range of colours and can be moulded into any shape?

It could only be one of the **synthetic** (manufactured) materials we know as **plastics**. All plastics are products of chemical reactions. They are used to manufacture food containers and packaging, ballpoint pens, plumbing materials, car parts, rubbish bins, cling films such as GLAD®Wrap and a multitude of other items.

5.9.2 Monomers and polymers

All of the synthetic materials we call plastics are **polymers**. However, not all polymers are synthetic. Cotton, wool, leather and rubber are examples of natural polymers.

Polymers are very large molecules that consist of many repeating units called **monomers**. Monomers are small molecules and most contain the element carbon. Polymer molecules may, therefore, contain thousands of carbon atoms. The other elements commonly found in monomers and polymers include hydrogen, oxygen, chlorine, fluorine and nitrogen.

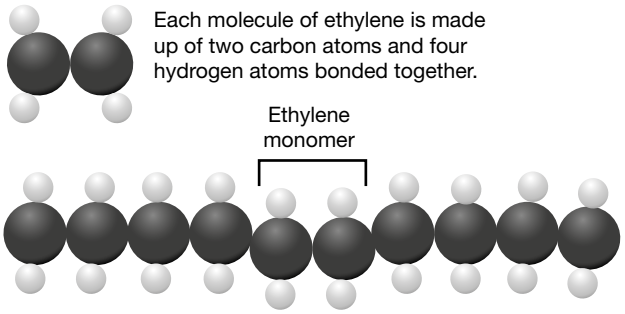

FIGURE 5.29 A polymer is made up of smaller units called monomers bonded together.

The polymer polyethylene is made of thousands of ethylene monomers all bonded together in long chains.

synthetic manufactured by people
plastics synthetic substances capable of being moulded
polymers molecules made up of repeating subunits of monomers joined together in long chains
monomer small repeating unit that makes up a polymer, usually containing carbon and hydrogen, and sometimes other elements

The chemical reactions that occur when polymers form can be modelled using plastic beads or blocks that click together to form a long chain. Each plastic bead or block represents a single monomer molecule. The long chain, which may contain thousands of monomers, represents a polymer molecule.

The prefix *poly* (meaning 'many') is often used when naming polymers. For example, polyvinyl acetate (PVA) is a polymer made from the monomer known as vinyl acetate.

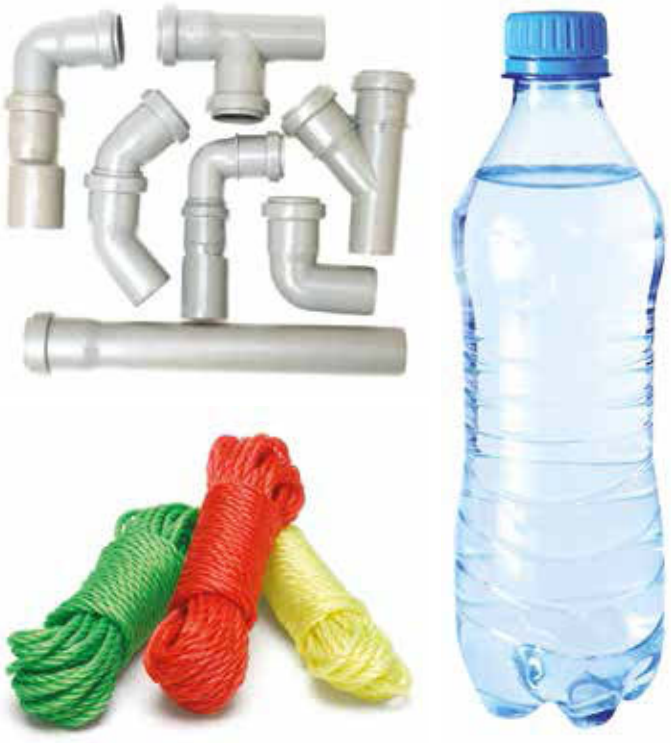

FIGURE 5.30 PVC pipes, polyethylene bottle and nylon rope

Synthetic polymers

Polyvinyl chloride, also known as PVC, is formed from the monomer vinyl chloride. PVC is light, rigid and doesn't corrode, making it ideal for use in drainage and sewerage pipes.

Polyethylene is formed from the monomer ethylene. It is light, tough and resistant to most acids and bases. Polyethylene is used to make plastic bags, soft-drink bottles, buckets, cling wrap and many other household products.

Nylon is one of a group of polymers known as polyamides, which are formed from monomers joined by amide bonds. It is used to make fabrics for clothing, ropes, guitar strings, machine parts and much more.

5.9.3 Co-polymers

Some polymers form when identical monomer units link together. Teflon, which is used as a non-stick coating on pans and baking trays, is a polymer of this type. Other polymers, such as nylon and synthetic rubber, are formed when two different monomers alternate in the chain, creating a **co-polymer**. The chemical reactions that join monomers together are known as **polymerisation** (polymer-forming) reactions.

polyvinyl chloride polymer formed from the monomer vinyl chloride; also known as PVC

polyethylene a material formed from the monomer ethylene

nylon a one of a group of polymers called polyamides used in clothing

co-polymer polymer in which two different monomers alternate

polymerisation chemical reaction joining monomers in long chains to form a polymer

on Resources

Interactivity Natural polymers (int-5747)

CASE STUDY: Making nylon

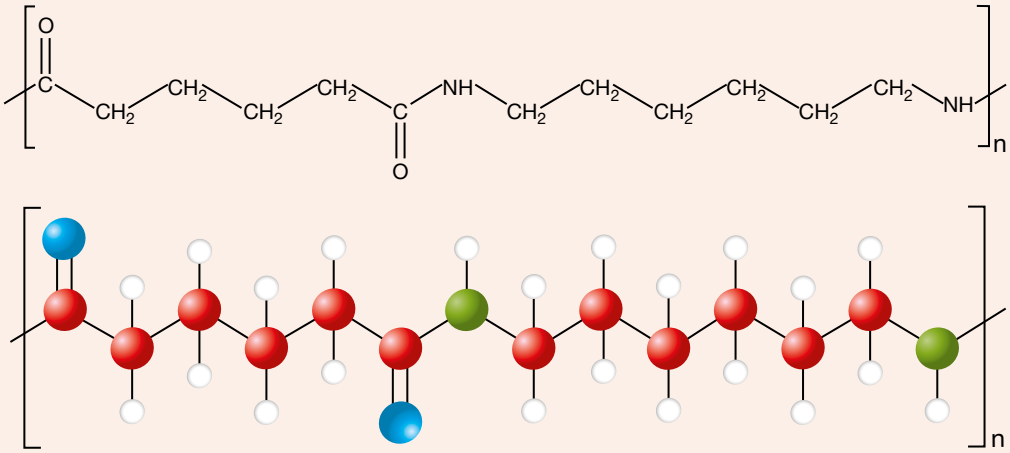

FIGURE 5.31 Nylon is a co-polymer.

A co-polymer is formed when two different monomers join together or polymerise. The two different monomers are shown in the figure 5.31; one begins and ends with a blue oxygen atom and the other begins and ends with a green nitrogen atom. When these two monomers join, a hydrogen ion is released from one and a hydroxide ion is released from the other. These form a water molecule, so this type of reaction is called a *condensation reaction*.

One of the many uses for nylon is in eyelash-lengthening mascara, where tiny threads of nylon are applied with a small brush that attach to the natural eyelash to make it appear longer.

5.9.4 Versatile polymers

A plastic fruit juice container and a toilet seat are both made from polymers, or plastics. Some plastics are flexible and soften when they are heated. They can be moulded easily into a variety of useful products such as milk and fruit juice containers, rubbish bins, spectacle lenses, electrical insulation and laundry baskets. Other plastics are quite rigid and do not soften when heated. These plastics are used to make items such as toilet seats, electrical switches, bench tops, outdoor furniture, lampholders and other products that require strength and rigidity.

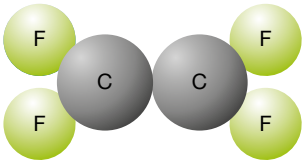

FIGURE 5.32 A tetrafluoroethene molecule; this is the monomer from which teflon is formed.

DISCUSSION

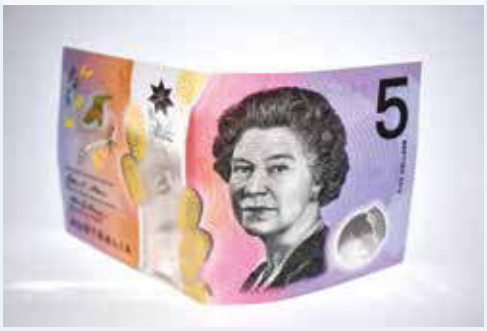

FIGURE 5.33 Australia's plastic notes

Australia was the first country in the world to use only plastic notes.

a. Research advantages and disadvantages of using plastic notes instead of paper notes.

b. Are any new types of money being designed? How do you think a new design could improve on plastic notes?

5.9.5 Two of a kind

Thermoplastic polymers soften when they are heated (see figure 5.35). They melt easily and can be moulded into useful products when hot. Polythene and PVC are examples of thermoplastic or thermosoftening polymers. Polythene (also called polyethylene or, more correctly, polyethene) is a soft plastic used to make cling film, squeeze bottles, milk crates and many other useful items. PVC has many different uses; for example, as shoe soles, mouthguards, drainpipes, floor tiles and packaging. The chains of monomer molecules in a thermoplastic polymer are able to slide past each other when the polymer is heated, allowing the plastic to soften and melt.

Thermosetting polymers do not soften when they are heated, but **char** (blacken) instead (see figure 5.36). They are hard, rigid and sometimes brittle. Bakelite, which is used to make electrical switches, doorhandles and lampholders, is a thermosetting polymer. Other thermosetting polymers such as melamine are used to make laminates for benchtops. In thermosetting polymers, the chains of monomer molecules are locked together firmly by chemical bonds between the chains, known as **crosslinks**. Strong heating can break down their structure, leaving the black element carbon.

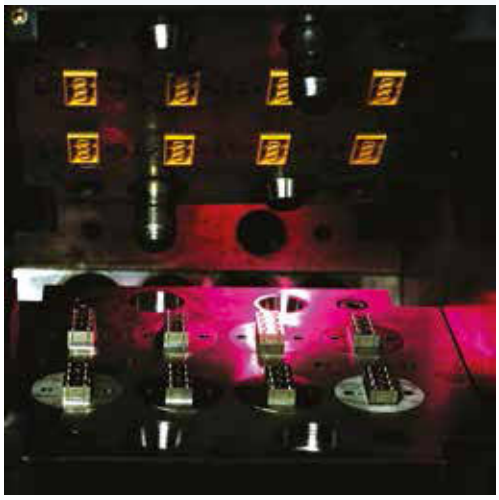

FIGURE 5.34 Lego blocks are produced using a thermoplastic polymer that is kept molten at 235 °C and then moulded under pressure.

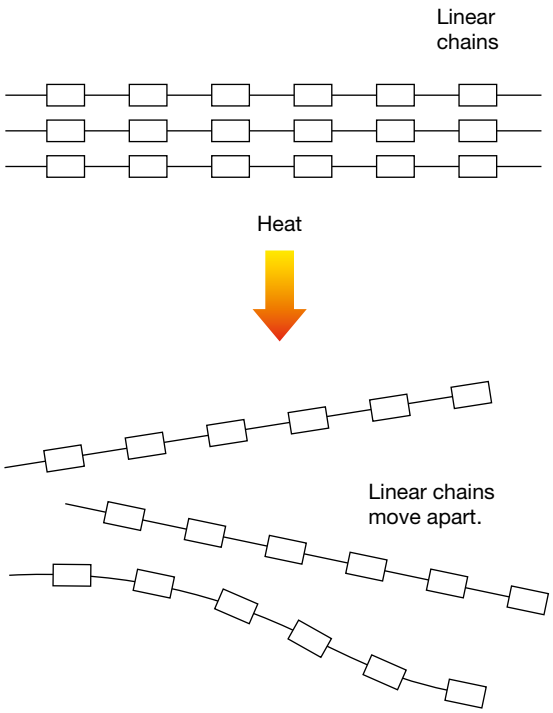

FIGURE 5.35 Structure of a thermoplastic polymer. The chains of monomer molecules are able to slide past one another when the polymer is heated.

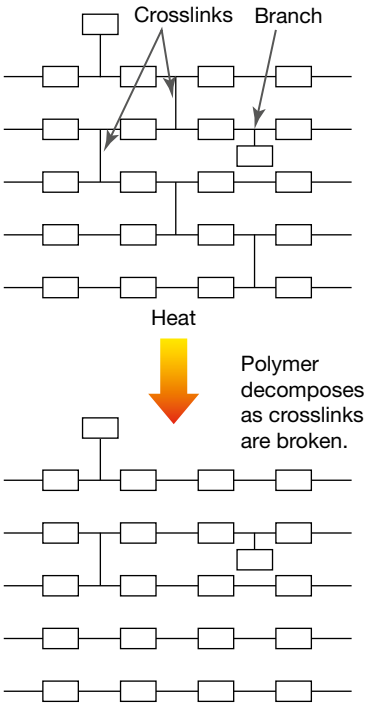

FIGURE 5.36 Structure of a thermosetting polymer. The chains of monomer molecules are locked firmly together.

thermoplastic plastics that soften when heated

thermosetting plastics that char when heated instead of softening

char become coated with black carbon when heated

crosslinks chemical bonds formed between polymer chains

eles-4174

CASE STUDY: Adding road markings

Road markings are sometimes made from thermoplastic polymer. The polymer is heated by a gas torch or hot roller and is applied directly onto the road. The thermoplastic can also be pre-made to include reflective glass pellets in it, which make the polymer reflect car head lights that shine on it at night.

DISCUSSION

Imagine if all the objects made from plastics suddenly disappeared. How would your life be changed? You may like to talk to someone over the age of 70 about life before plastics.

on Resources

eWorkbook	Polymers (ewbk-4811)
Video eLessons	Addition polymerisation (eles-2481) A 3-D printer (eles-2720)
Interactivity	Making polymers (int-3849)
assesson	Additional automatically marked question sets

5.9 Exercise

learnon

To answer questions online and to receive **immediate feedback** and **sample responses** for every question, go to your learnON title at www.jacplus.com.au.

Select your pathway

LEVEL 1	LEVEL 2	LEVEL 3
Questions 1, 2, 3, 7	Questions 4, 5, 8, 10, 11	Questions 6, 9, 12, 13

Remember and understand

1. MC Which of the following is NOT a polymer?
   - A. PVC
   - B. Nylon
   - C. Polyethylene
   - D. Carbon
2. Explain what polymers are and provide one difference between synthetic and natural polymers.
3. MC Which element is contained in most monomers and polymers?
   - A. Chlorine
   - B. Fluorine
   - C. Carbon
   - D. Hydrogen
4. Explain why all the polymers are made up of long chains of hydrocarbons.
5. Explain the difference between a polymer and a co-polymer. Give one example for each.
6. For each of the following, identify if you would use a thermosetting or thermoplastic polymer. Provide a reason for each response.
   - a. Bucket
   - b. Toothbrush
   - c. Door handle
   - d. Saucepan handle

Apply and analyse

7. Identify the polymer formed from the following monomers.
   a. Ethene
   b. Styrene
   c. Propene
8. Explain the advantage and disadvantage of thermoplastic over thermosetting. Give one example for each.
9. Explain the process of crosslinking and identify where this process is used.
10. Explain what versatile polymers are and their advantages over other types of polymers.

Evaluate and create

11. SIS Design an experiment to compare the strength of plastic supermarket bags with the strength of other types of bags. Ensure your tests are fair.
12. SIS Thermosoftening plastics are usually sold to manufacturers in the form of powders or small granules. Find out about the following ways of molding the granules into useful products.
    a. Vacuum forming
    b. Calendering
    c. Blow moulding
13. SIS Most plastics undergo photodegradation. What does this mean? Design a fair test to investigate photodegradation.

Fully worked solutions and sample responses are available in your digital formats.

5.10 Rates of reaction

LEARNING INTENTION

At the end of this subtopic you will be able to explain how factors such as temperature, particle size, concentration or abundance, and presence of a catalyst or enzyme affect the rate of a chemical reaction.

5.10.1 Reaction rate

The rate at which chemical reactions occur varies. Some reactions occur within a fraction of a second, while others may take days or even years. Sometimes it is necessary or convenient to speed up a chemical reaction.

The speed, or **rate**, of a reaction can be very important. We need to know how long food will take to cook or how long it will take for a medicine such as an antacid to make us feel better. Controlling the rate at which reactions occur is therefore of great interest to scientists. Increasing the temperature, the surface area of solid reactants, the concentration of the reactants or, in some cases, the exposure to light can increase the rate of chemical reactions.

Change the amount

The burning of wood is a combustion reaction. When you're out camping, you might want to boil your billy quickly or maybe just get warm by the fire. You could speed up the rate of burning by fanning the flames of the fire. This increases the amount of oxygen reaching the wood. This is an example of changing the amount, or concentration, of a reactant. Another way is by adding more firewood and in smaller pieces to increase the surface area available to combust.

rate how fast an event happens; e.g. the speed of a reaction

Change the temperature

Many types of organism are found in food. Chemical reactions that spoil food take place in microbes. Refrigeration cools the food and the microbes. This makes the chemical reactions inside the microbes slow down and so the food keeps for longer.

Heating things up can make a reaction happen more quickly. Think of frying an egg. If you do it on a low flame, it takes longer than if you use a high flame. Heating makes the particles in the reactants move faster and collide more often. This helps to speed up the reaction.

Change the surface area

Bath bombs are sold as solid balls. When they are added to water, the chemicals inside them begin to dissolve. The ball slowly disappears. But what if the same bath bomb was crushed into smaller pieces? A much larger surfce area comes in contact with the water, and the bath bomb dissolves much more quickly.

on Resources

Interactivity Reaction rates (int-0230)

5.10.2 Catalysed reactions

Another way to increase the rate of a reaction is to use a **catalyst**. Catalysts are not changed by the reaction. There is always as much catalyst present at the end of a reaction as there was at the start. Catalysts work by helping bonds to break more easily; therefore, the reactants need less energy to react and the reaction is faster. A catalyst can be recovered and used again and again. We all make use of catalysts every day. Cars have catalytic converters; contact lenses are cleaned using a catalysed chemical reaction; and there are catalysts in the food you eat every day. There are also thousands of catalysts in your body without which you could not live. These biological catalysts are called **enzymes**.

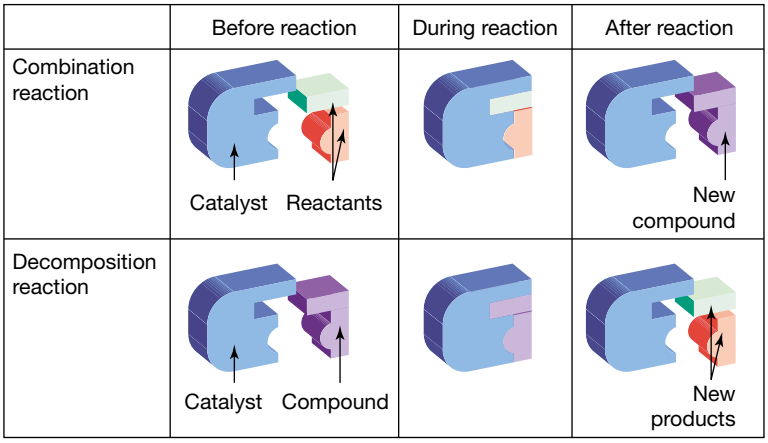

FIGURE 5.37 How catalysts work

Catalysts in industry

Industry makes use of many catalysts. For example:

- Iron and iron oxide are used to catalyse the production of ammonia gas. Ammonia is used to make fertilisers and explosives.
- Vanadium oxide (V_2O_5) is used in the production of sulfuric acid. One important reaction in this process, between sulfur dioxide gas and oxygen, has a very slow rate at room temperature. However, it proceeds rapidly at 450 °C in the presence of a vanadium oxide catalyst according to the equation:

$$2SO_2(g) + O_2(g) \xrightarrow[450\ °C]{V_2O_5} 2SO_3(g)$$

Note that the catalyst is written above the arrow and not on the side of the reactants. It is not changed as the reaction takes place.

catalyst chemical that speeds up reactions but is not consumed in the reaction

enzymes biological catalysts that speed up reactions

- Crystalline substances made of aluminium, silicon and oxygen called **zeolites** are used to 'crack' (break up) the large molecules in crude oil to form the smaller molecules, such as octane, found in petrol.

Everyday catalysts

In the confined space of the internal combustion engine, the fuel does not completely react with oxygen. As a result, carbon monoxide (CO), a highly poisonous gas, is produced. Nitrogen oxides are other harmful gases produced by car engines. In order to reduce the amount of pollution from these gases, cars are fitted with catalytic converters as part of the exhaust system (see figure 5.38). These converters have a honeycombed surface that is coated with the metals platinum and rhodium, and with aluminium oxide (see figure 5.39). At the catalyst surface, the nitrogen oxides are converted to less harmful gases and the carbon monoxide is reacted with more oxygen to form carbon dioxide according to the equation:

$$2CO(g) + O_2(g) \longrightarrow 2CO_2(g)$$

Catalysts can also help clean your contact lenses. One cleaning product makes use of a platinum catalyst. A solution of hydrogen peroxide (H_2O_2) is poured into a small container that contains a platinum-coated disc. The platinum causes the peroxide to decompose according to the reaction:

$$2H_2O_2(aq) \xrightarrow{\text{platinum}} 2H_2O(l) + O_2(g)$$

Any microbes not tolerant to oxygen on the contact lenses are killed by the oxygen released.

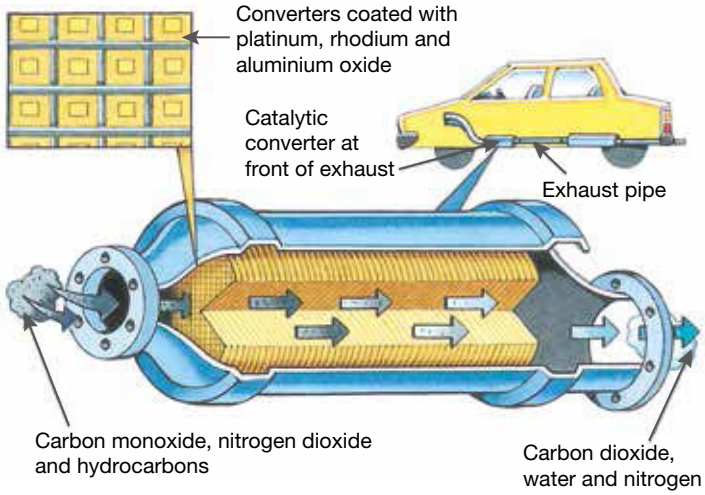

FIGURE 5.38 Catalytic converters have a large surface area and are coated with a metal catalyst.

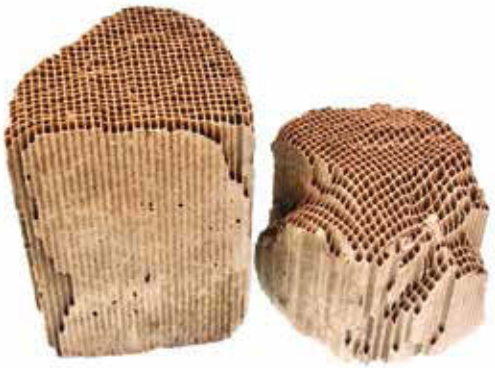

FIGURE 5.39 The honeycombed surface of catalytic converters helps to maximise their surface area and help convert harmful gases into harmless ones.

on Resources

Video eLesson A platinum disc catalyst (eles-2719)

zeolites crystalline substances consisting of aluminium, silicon and oxygen that are used as catalysts to break up large molecules in crude oil

Catalysts in living things

Almost every one of the chemical reactions that take place in your body is controlled by an enzyme. Enzymes are large protein molecules essential for digesting food, breaking down toxic waste products, and numerous other chemical processes that keep you alive and healthy. Enzymes are also used to make bread, cheese, vinegar and many other food products. Generally the reactants are called **substrates**. The enzyme **amylase**, which is present in your saliva, is involved in the breakdown of starch into sugar.

Your liver contains an enzyme called **catalase**. Catalase speeds up the breakdown of hydrogen peroxide, a toxic waste product produced in your cells.

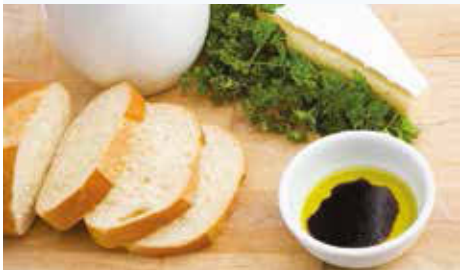

FIGURE 5.40 Enzymes are used to make many food products, including bread, cheese and vinegar.

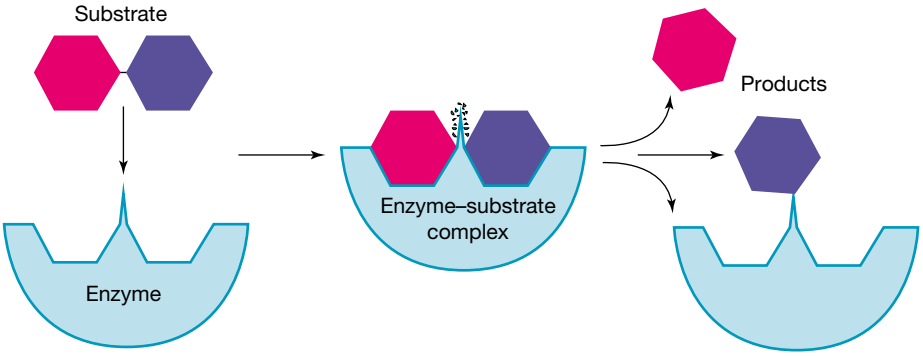

FIGURE 5.41 An example of an enzyme catalysed reaction

substrate a molecule acted upon by an enzyme

amylase enzyme in saliva that breaks down starch into sugar

catalase enzyme in the liver involved in the breakdown of hydrogen peroxide, a toxic waste product from cells in the body

elog-0564

INVESTIGATION 5.5

A liver catalyst

Aim

To observe the effect of a catalyst on a decomposition reaction

Materials

- heatproof mat
- 2 test tubes and test-tube rack
- 20% hydrogen peroxide solution
- spatula
- fresh liver
- safety glasses
- mortar and pestle

Method

1. Pour hydrogen peroxide to a depth of 3 cm into the test tubes. Label the test tubes 1 and 2.
2. Grind a small piece of liver in the mortar and pestle. Add liver to test tube 1 only.

Results

Design a table and outline your observations for test tube 1 and test tube 2.

Discussion

1. What effect did the liver have on the breakdown of hydrogen peroxide?
2. What evidence suggests that a chemical reaction has taken place?
3. Suggest a reason the liver was ground up before it was placed in the hydrogen peroxide solution.
4. What is the function of test tube 2?

Conclusion

Write a conclusion for this investigation, linking this back to the aim of the investigation.

Resources

eWorkbook	Speeding up reactions (ewbk-4813)
assesson	Additional automatically marked question sets

5.10 Exercise

learnon

To answer questions online and to receive **immediate feedback** and **sample responses** for every question, go to your learnON title at www.jacplus.com.au.

Select your pathway

LEVEL 1	LEVEL 2	LEVEL 3
Questions	Questions	Questions
1, 3, 4	2, 5, 6, 8	7, 9, 10

Remember and understand

1. MC What is a catalyst?
   - A. A catalyst is a chemical that helps speed up a reaction but is not changed by the reaction.
   - B. A catalyst is a chemical that slows down a reaction but is not changed by the reaction.
   - C. A catalyst is a chemical that speeds up a reaction and will be changed by the reaction.
   - D. A catalyst is a chemical that slows down a reaction and will be changed by the reaction.
2. Explain why catalysts are important to industry. Provide at least three examples.
3. Explain what enzymes are and why they are needed for our bodies.
4. Describe the different ways to speed up a chemical reaction.
5. SIS A basic homemade bread recipe suggests this step:
   Dissolve yeast and 1/2 teaspoon sugar in lukewarm water and let stand until bubbles form on surface.
   Explain why the yeast is added to lukewarm water.

Apply and analyse

6. Explain why catalytic converters have a honeycombed surface.
7. Explain why leaded petrol cannot be used in cars fitted with catalytic converters.
8. SIS Research the production of cheese. Find out the enzymes used to produce a range of cheeses. Summarise your findings.

Evaluate and create

9. SIS Several diseases are caused by the body's failure to produce a particular enzyme. Phenylketonuria (PKU) and galactosemia are two such diseases. Research one of these diseases and present a report about their causes and treatment.
10. SIS Cooking potatoes in the oven is an example of a chemical reaction. Design an experiment that outlines at least two ways of changing the speed of the reaction involved in cooking potatoes.

Fully worked solutions and sample responses are available in your digital formats.

5.11 Thinking tools — Target maps

5.11.1 Tell me

What is a target map?

A target map is a very useful thinking tool that can assist you to identify (target) which concepts are relevant to the topic and which concepts are not relevant to the topic. They are sometime called circle maps.

Why use a target map?

Target maps identify and describe the subtopics and concepts that relate to the topic of content. Compared to other maps (such as single bubble maps or mind maps), target maps separate ideas into relevant and non-relevant material, providing a point of focus at a glance.

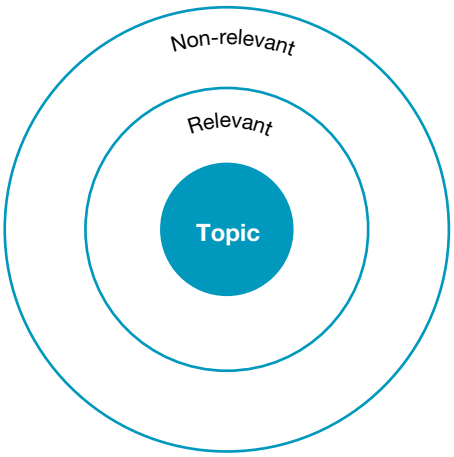

FIGURE 5.42 Setting up a target map

5.11.2 Show me

To create a target map:

1. Draw three concentric circles on a sheet of paper.
2. Write the topic in the centre circle.
3. In the next circle, write words and phrases that are relevant to the topic.
4. In the outer circle, write words and phrases that are not relevant to the topic.

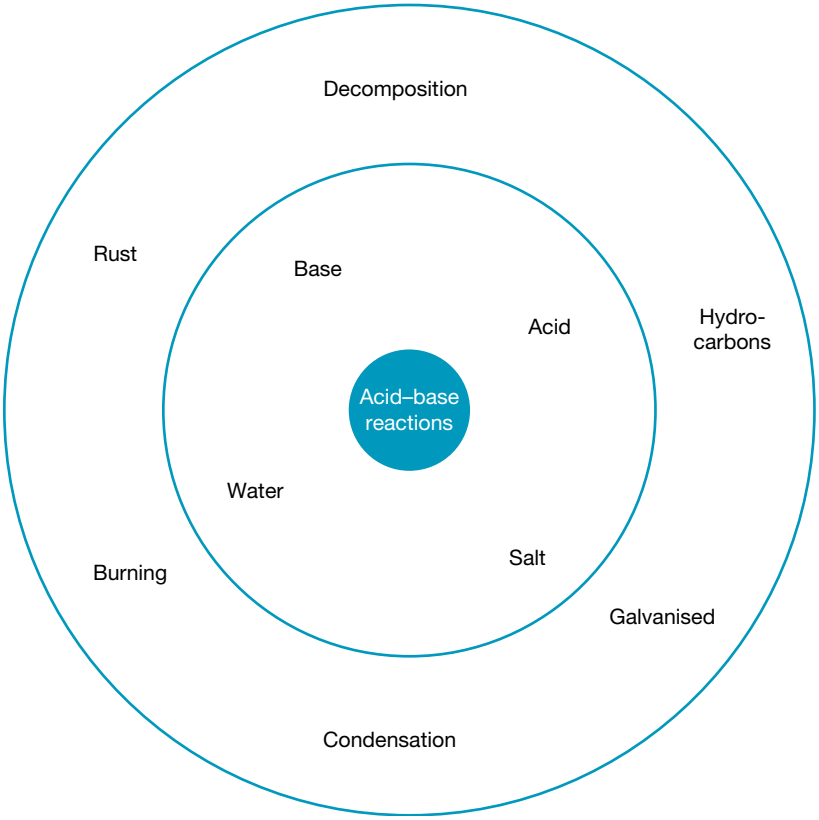

FIGURE 5.43 A target map of acid–base reactions

5.11.3 Let me do it

5.11 ACTIVITIES

1. Create a target map of different factors that can change the rate of a chemical reaction. Try to include at least eight terms.
2. Use the following terms to construct target maps that are relevant to the following.
   a. All chemical reactions
   b. Combustion reactions
   c. Corrosion reactions

   Terms:
   - Decomposition
   - Hydrocarbons
   - Galvanised
   - Condensation
   - Burning
   - Rust
   - Base
   - Acid
   - Salt
   - Water
   - Precipitate
   - Oxygen
   - Melting
   - Energy absorbed
   - Reactants
   - Products
   - Evaporation
   - Broken bonds
3. Use the following terms to create target maps that are relevant to the following.
   a. Salts
   b. Fuels
   c. Catalysts

   Terms:
   - Biogas
   - Sodium chloride
   - Platinum
   - Enzymes
   - Methane
   - Propane
   - Magnesium chloride
   - Sodium acetate
   - Coal
   - Ethanol
   - Zeolites
   - Copper nitrate
   - Hydrocarbons
   - Vanadium oxide
   - Amylase
   - Sodium sulfate

Fully worked solutions and sample responses are available in your digital formats.

5.12 Project — Flavour fountain

5.12.1 Scenario

The Sparky Cola Corporation has a series of advertisements for which they are famous that always involve a Mentos lolly being dropped by various means into a plastic bottle of Sparky Cola, causing a huge foaming jet to burst out of the bottle. As a good science student, you know that the jet is the result of the carbon dioxide dissolved in the cola being able to form sizable gas bubbles very quickly on the rough surface of the lolly. You may well have even done this trick yourself.

Sparky Cola have decided that they want bigger jets than ever before and they pride themselves on using real video footage rather than CGI. They are providing a special prize at the next Science Fair for the project that determines how the biggest jet can be produced from a single Mentos lolly and 600 mL of cola. You are to provide not only a scientific report but also video footage of your highest fountain that they can use in their next ad. You and your friends are determined to win the cash prize at the Science Fair and the TV fame for your Flavour Fountain footage!

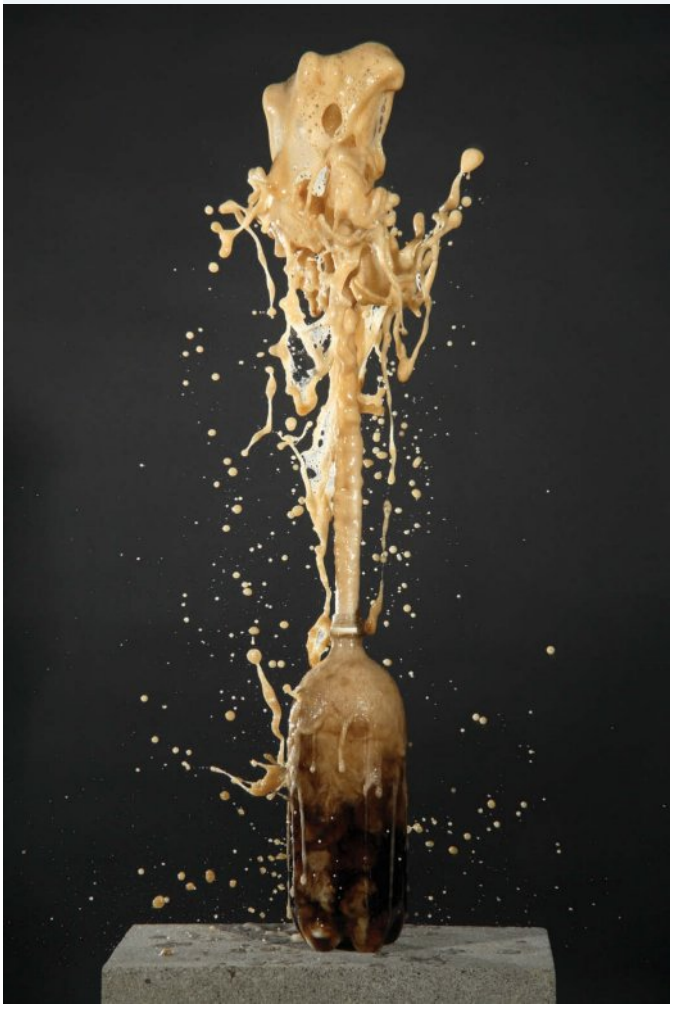

FIGURE 5.44 Carbon dioxide dissolved in cola to form sizable gas bubbles very quickly

5.12.2 Your task

You will design and carry out an investigation that will test a number of different factors (for example, regular cola or diet cola) to determine which will produce the highest cola fountain from a 600 mL plastic bottle of cola and a Mentos lolly. Your findings will be presented in the form of a scientific report. You will also produce video footage of the highest fountain that you can make using what you have discovered.

on Resources

ProjectsPLUS Flavour fountain (pro-0114)

5.13 Review

Access your topic review eWorkbooks

Topic review Level 1	Topic review Level 2	Topic review Level 3
ewbk-4815	ewbk-4817	ewbk-4819

on Resources

5.13.1 Summary

Chemical formulae and equations

- Chemical equations use formulae to show how atoms in a reaction rearrange to form new products.
- Chemical equations should always be balanced with the same number of atoms in the reactants and the products.

Precipitation reactions

- When ionic compounds are soluble in water, the ions are able to separate and form an aqueous solution.
- When a insoluble compound forms in a reaction, it forms a solid precipitate which is insoluble.
- During reactions, mass is conserved — and the mass of the products equals the mass of the reactants.

Dangerous goods and hazardous substances

- Many chemicals can be health hazards. Dangerous goods and hazardous substances must have appropriate hazard warnings to alert people to these risks.
- Safety data sheets and risk assessments are vital in any experiment to understand the chemicals in use, and to assess and minimise any risks.

Types of chemical reactions

- Redox reactions involve the transfer of electrons between reactants through the processes of reduction and oxidation.
- Corrosion is a type of oxidation reaction in which a metal rusts and is eaten away.
- Displacement reactions involve the replacement of a less reactive element in a reactant with a more reactive element.
- Combustion reactions involve the burning of a substance in oxygen, often leading to the production of carbon dioxide and water.
- Decomposition reactions involve a compound breaking down into simpler compounds of elements. Combination reactions are the opposite to this, and involve two or more elements or compounds combining to form a larger compound.

Batteries and electrolysis

- The chemical reactions that produce electrical energy in batteries (electric cells) are redox reactions, involving the transfer of electrons.
- Electrolysis is a process in which an electric current is passed through molten ore or liquid, and can be used to extract metals.

Producing salts

- Neutralisation reactions are reactions occurring between an acid and a base, which leads to the production of a salt (such as sodium chloride or magnesium sulfate).

Fuels and hydrocarbons

- Fossil fuels, such as coal, natural gas and oil, are non-renewable resources that can be burnt through combustion reactions to convert energy.
- Many alternatives to fossil fuels are available, such as biofuels and biogas, and these are renewable.

Polymers

- Polymers are large molecules made of repeating units called monomers.
- Thermoplastic polymers soften when they are heated. Thermosetting polymers do not soften when they are heated and char instead.

Rates of reaction

- The rate or speed of a reaction can be changed by changing the amount of substance, the temperature or the surface area.
- Catalysts (or enzymes in the body) are chemicals that speed up the rate of the reaction, but are not used up.

5.13.2 Key terms

amylase enzyme in saliva that breaks down starch into sugar
aqueous solution solution in which water is the solvent
biofuels fuels manufactured from plant or animal material
biogas gas made from plant or animal waste
biomass material produced by living organisms
catalase enzyme in the liver involved in the breakdown of hydrogen peroxide, a toxic waste product from cells in the body
catalyst chemical that speeds up reactions but is not consumed in the reaction
char become coated with black carbon when heated
chlorophyll the green-coloured chemical in plants that absorbs the light energy used in photosynthesis
coal a sedimentary rock formed from dead plants and animals that were buried before rotting completely
combination reactions chemical reaction in which two substances, usually elements, combine to form a compound
combustion reactions chemical reaction in which a substance reacts with oxygen and heat is released
co-polymer polymer in which two different monomers alternate
corrosion chemical reactions that wear away a metal
crosslinks chemical bonds formed between polymer chains
dangerous goods chemicals that could be dangerous to people, property or the environment
decomposition reactions chemical reactions in which one single compound breaks down into two or more simpler chemicals
displacement reactions chemical reactions in which a less reactive element in a reactant is replaced by a more reactive element
electric cell battery where electrons are transferred from one reactant to another through the wires that make up the electric circuit
electrolysis passing an electric current through the molten ore or liquid
electron transfer movement of electrons from one atom, ion or molecule to another
enzymes biological catalysts that speed up reactions
equation statement describing a chemical reaction, with the reactants on the left and the products on the right separated by an arrow
ethanol the common drinking alcohol with molecules containing two carbon atoms
fermentation a chemical process in which the glucose is broken down to ethanol by the action of yeast
fossil fuels substances such as coal, oil and natural gas that have formed from the remains of ancient organisms
fraction part of a mixture
fractional distillation distillation of a mixture of substances with different boiling points
galvanised describes a metal coated with a more reactive metal that will corrode first, preventing metal from corroding
hazardous substances chemicals that have an effect on human health
hydrocarbons compounds containing only carbon and hydrogen
ionic compounds compounds containing positive and negative ions held together by the electrostatic force

monomer small repeating unit that makes up a polymer, usually containing carbon and hydrogen, and sometimes other elements
neutralisation reaction between an acid and a base
nylon a group of polymers called polyamides used in clothing
oxidation chemical reaction involving the loss of electrons by a substance
photochromic describes lenses made from glass that darkens in bright light
photosynthesis food-making process in plants
plastics synthetic substances capable of being moulded
polyethylene a material formed from the monomer ethylene
polymers molecules made up of repeating subunits of monomers joined together in long chains
polymerisation chemical reaction joining monomers in long chains to form a polymer
polyvinyl chloride polymer formed from the monomer vinyl chloride; also known as PVC
precipitate solid product of a chemical reaction that is insoluble in water
precipitation reaction chemical reaction in which there is a water insoluble product
rate how fast an event happens; e.g. the speed of a reaction
redox reaction chemical reaction involving oxidation and reduction; that is, electron transfer
reduction chemical reaction involving the gain of electrons by a substance
risk assessment document outlining the potential hazards of an experiment and providing protective measures to minimise risk
safety data sheet (SDS) a document containing important information about hazardous chemicals
salt one of the products of the reaction between an acid and a base
substrate a molecule acted upon by an enzyme
synthetic manufactured by people
thermoplastic plastics that soften when heated
thermosetting plastics that char when heated instead of softening
zeolites crystalline substances consisting of aluminium, silicon and oxygen that are used as catalysts to break up large molecules in crude oil

on Resources

Digital document	Key terms glossary (doc-34932)
eWorkbooks	Study checklist (ewbk-4821) Literacy builder (ewbk-4822) Crossword (ewbk-4824) Word search (ewbk-4826)
Practical investigation eLogbook	Topic 5 Practical investigation eLogbook (elog-0554)

5.13 Exercise

learnON

To answer questions online and to receive **immediate feedback** and **sample responses** for every question, go to your learnON title at www.jacplus.com.au.

Select your pathway

LEVEL 1	LEVEL 2	LEVEL 3
Questions	Questions	Questions
1, 2, 5, 7, 8, 15	6, 9, 11, 12, 14, 16, 18	3, 4, 10, 13, 17, 19, 20

Remember and understand

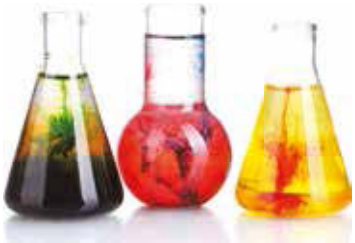

1. **MC** What is the only reliable evidence indicating that a chemical reaction has taken place?
   - **A.** A change in temperature
   - **B.** A change in state
   - **C.** Formation of a new substance
   - **D.** Disappearance of one or more reactants
2. Outline what a polymer is and outline why plastics are often considered polymers.
3.

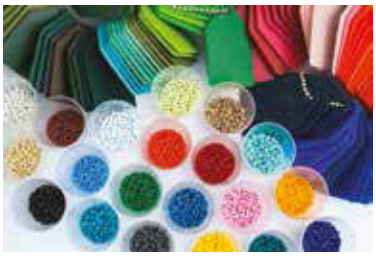

Complete the following sentences.

   _____ are made by joining _____ together with covalent _____. In some polymers, only one type of monomer forms the chain. In others, two different monomers alternate along the chain.

4. When an aqueous solution of barium hydroxide reacts with an aqueous solution of ammonium hydroxide, the temperature of the products becomes low enough to freeze water.
   - **a.** What is an aqueous solution?
   - **b.** This is an example of an exothermic chemical reaction. True or false?
   - **c.** Where does the energy transferred to or from the reactants go?
5. **MC** Which of the following is a balanced equation?
   - **A.** $Na + 2Cl \longrightarrow 2NaCl$
   - **B.** $MgO + 2HCl \longrightarrow MgCl + H_2$
   - **C.** $MgO + 2HCl \longrightarrow MgCl_2 + H_2O$
   - **D.** $2Na + Cl \longrightarrow 2NaCl$
6. Using the following table, write the three steps and the final balanced equation and show physical state symbols.

TABLE The process for balancing a chemical equation

Balancing a chemical equation	Example: Ethene gas will burn in air in a combustion reaction. This type of reaction produces CO_2 and H_2O.		
Step 1: Start with the word equation and name all of the reactants and products.	_____ gas +_____ gas $\longrightarrow$ carbon dioxide + water		
Step 2: Replace the words in the word equation with formulae.	Ethene gas = C_2H_4 Oxygen gas = _____ (reactants) _____ = CO_2 Water vapour = _____ (products)		
Step 3: Count the number of atoms of each element (represented by the formulae of the reactants and products). Balance the equation	**Element**	**Reactants**	**Products**
	C		
	H		
	O		
Step 4: Rewrite the equation ensuring it is balanced. Include the states.	_____ $\longrightarrow$ _____		

7.

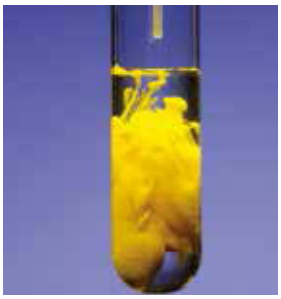

MC Which of the following are products of the reaction between silver nitrate and sodium chloride?
   A. Silver nitrate and sodium chloride
   B. Nitrogen chloride and silver sodium
   C. They do not react so there will be no products
   D. Silver chloride and sodium nitrate

Apply and analyse

8. The two reactants in the chemical reaction taking place in the test tube shown are aqueous solutions.
   Identify and describe the type of chemical reaction taking place.
9. **SIS** Many chemicals are classified as dangerous goods and/or hazardous substances. Explain these two terms and what can be done to reduce accidents while undertaking experiments in a lab.
10. Write a balanced equation with states for the following reactions.
    a. Aluminium metal + oxygen gas ⟶ solid aluminium oxide
    b. Solid carbon + oxygen gas ⟶ carbon dioxide gas
    c. Copper(II) sulfate solution + sodium hydroxide solution ⟶ solid copper(II) hydroxide + sodium sulfate solution
11. Identify the reaction type for each of the reactions listed in the following table.

TABLE Different types of chemical reactions

	Reaction	Reaction type
a.	Aluminium metal + oxygen gas ⟶ solid aluminium oxide	
b.	Potassium metal + oxygen gas ⟶ solid potassium oxide	
c.	Solid copper carbonate ⟶ solid copper oxide + carbon dioxide gas	
d.	Iron metal + sulfur powder (S_8) ⟶ solid iron sulfide (FeS_2)	
e.	Copper sulfate solution + zinc metal ⟶ copper metal + zinc sulfate solution	
f.	Copper(II) sulfate solution + sodium hydroxide solution ⟶ solid copper(II) hydroxide + sodium sulfate solution	
g.	Solid magnesium hydroxide + hydrochloric acid ⟶ magnesium chloride + water	

12. Identify which of the reactions listed in the following table are redox reactions. Justify your response.

TABLE Examples of redox reactions

	Reactions	Are they redox reactions?
a.	Aluminium metal + oxygen gas ⟶ solid aluminium oxide	
b.	Potassium metal + oxygen gas ⟶ solid potassium oxide	
c.	Solid carbon + oxygen gas ⟶ carbon dioxide gas	
d.	Solid copper carbonate ⟶ solid copper oxide + carbon dioxide gas	
e.	Iron metal + sulfur powder (S_8) ⟶ solid iron sulfide (FeS_2)	
f.	Copper sulfate solution + zinc metal ⟶ copper metal + zinc sulfate solution	
g.	Copper(II) sulfate solution + sodium hydroxide solution ⟶ solid copper(II) hydroxide + sodium sulfate solution	
h.	Solid magnesium hydroxide + hydrochloric acid ⟶ magnesium chloride + water	

13. Describe (in words) the chemical transformation that takes place in a biogas digester.
14. One of the chemical reactions used during the production of sulfuric acid makes use of the catalyst vanadium oxide (V_2O_5). The chemical equation for this reaction is:

$$2\,SO_2(g) + O_2 \xrightarrow{V_2O_5} 2\,SO_3(g)$$

Why doesn't V_2O_5 appear as one of the reactants?

15. Predict the salts that would result from the neutralisation reaction between the following.
    a. Magnesium oxide and hydrochloric acid
    b. Copper(II) oxide and sulfuric acid
    c. Sodium hydroxide and acetic acid
    d. Sodium oxide and nitric acid.

Evaluate and create

16. SIS In an experiment to test the effect of the amount of liver on the breakdown of hydrogen peroxide, the following results were obtained.

Mass of liver (g)	Volume of oxygen released (cm^3)
0.5	2.5
1.0	5.1
2.0	9.8
2.5	11.5

    a. MC Which of the following is the correct word equation for the reaction occurring in the experiment?
        A. water + oxygen $\longrightarrow$ hydrogen peroxide
        B. hydrogen peroxide $\longrightarrow$ water + oxygen
        C. hydrogen peroxide $\longrightarrow$ water and carbon dioxide
        D. water + carbon dioxide $\longrightarrow$ hydrogen peroxide
    b. Graph the results of the experiment.
    c. What does the graph show about the effect of the liver on the rate of this reaction?
    d. Why does the liver affect this reaction?
17. How does fractional distillation allow for the separation of hydrocarbons? Draw a diagram to show this.
18. Research and explain how methane is produced and how it affects our environment.
19. Explain how temperature, surface area and concentration could affect the rate of reactions. Summarise an experiment that would allow you to show this.
20. SIS Research the relationship between the number of carbon atoms in hydrocarbon and the boiling point of the hydrocarbon. Provide data to show this.

on Resources

eWorkbook Reflection (ewbk-3038)

teachon

Test maker
Create customised assessments from our extensive range of questions, including teacher-quarantined questions.
Access the assignments section in learnON to begin creating and assigning assessments to students.

RESOURCE SUMMARY

on Resources

Below is a full list of **rich resources** available online for this topic. These resources are designed to bring ideas to life, to promote deep and lasting learning and to support the different learning needs of each individual.

5.1 Overview

eWorkbooks
- Topic 5 eWorkbook (ewbk-4788)
- Starter activity (ewbk-4790)
- Student learning matrix (ewbk-4792)

Video eLesson
- Chemical reactions (eles-4172)

Practical investigation eLogbook
- Topic 5 Practical investigation eLogbook (elog-0554)

5.2 Chemical formulae and equations

eWorkbooks
- Chemical equations (ewbk-4793)
- Balancing chemical equations (ewbk-4795)
- A world of reactions (ewbk-4797)

Interactivity
- Balancing chemical equations (int-0677)

5.3 Precipitation reactions

eWorkbook
- Precipitation (ewbk-4799)

Video eLessons
- Precipitation (eles-2058)
- Priestley and the Law of Conservation of Mass (eles-1767)

Practical investigation eLogbook
- Investigation 5.1: Will it precipitate? (elog-0556)

5.4 Chemicals can be a health hazard

eWorkbook
- Understanding chemical hazards (ewbk-4801)

Video eLesson
- Saving acid wetlands (eles-1072)

Interactivities
- Hazardous substances (int-5891)
- The components of a risk assessment (int-8099)

Weblinks
- RiskAssess for Schools
- WorkSafe

5.5 Reaction types

eWorkbooks
- Metal displacement (ewbk-4803)
- Corrosion and combustion (ewbk-4805)

Video eLessons
- Sodium metal reacts with liquid (eles-2717)
- Displacement reaction between copper wire and silver (eles-2714)
- Burning a candle (eles-2715)
- Magnesium burning (eles-2716)

Practical investigation eLogbook
- Investigation 5.2: Decomposing zinc carbonate (elog-0558)

Interactivity
- Time Out: 'Reactions' (int-0759)

5.6 Batteries and electrolysis

Practical investigation eLogbook
- Investigation 5.3: Making a Daniell Cell (elog-0560)

5.7 Producing salts

eWorkbooks
- Acids, bases and neutralisation (ewbk-4807)
- Neutralisation and salts (ewbk-4809)

Practical investigation eLogbook
- Investigation 5.4: Exploring neutralisation reactions (elog-0562)

5.8 Fuels and hydrocarbons

Video eLessons
- Methane bubbles (eles-2718)
- Fractional distillation of crude oil (eles-4173)

5.9 Polymers

eWorkbook
- Polymers (ewbk-4811)

Video eLessons
- Addition polymerisation (eles-2481)
- A 3-D printer (eles-2720)
- Road worker painting road markings (eles-4174)

Interactivities
- Natural polymers (int-5747)
- Making polymers (int-3849)

5.10 Rates of reaction

eWorkbook
- Speeding up reactions (ewbk-4813)

Video eLesson
- A platinum disc catalyst (eles-2719)

Interactivity
- Reaction rates (int-0230)

Practical investigation eLogbook
- Investigation 5.5: A liver catalyst (elog-0564)

5.12 Project — Flavour fountain

ProjectsPLUS
- Flavour fountain (pro-0114)

5.13 Review

Digital document
- Key terms glossary (doc-34932)

eWorkbooks
- Topic review Level 1 (ewbk-4815)
- Topic review Level 2 (ewbk-4817)
- Topic review Level 3 (ewbk-4819)
- Study checklist (ewbk-4821)
- Literacy builder (ewbk-4822)
- Crossword (ewbk-4824)
- Word search (ewbk-4826)
- Reflection (ewbk-3038)

Practical investigation eLogbook
- Topic 5 Practical investigation eLogbook (elog-0554)

To access these online resources, log on to **www.jacplus.com.au**.

6 The mysterious universe

LEARNING SEQUENCE

6.1 Overview 414
6.2 Observing the night sky 416
6.3 Stars — A life story 421
6.4 The changing universe 429
6.5 How it all began 433
6.6 Eyes on the universe 439
6.7 Thinking tools — Matrixes 445
6.8 Review 446

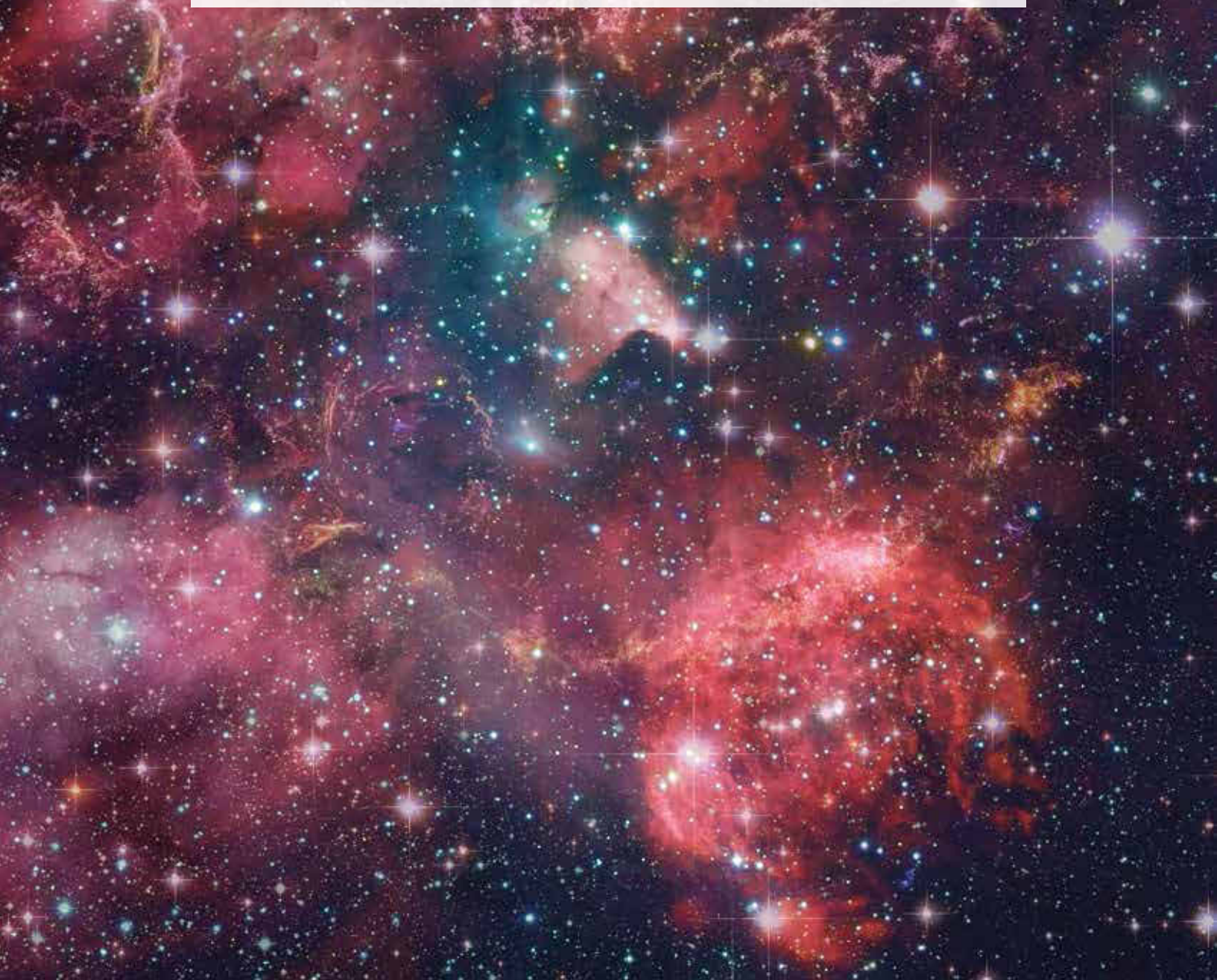

6.1 Overview

Numerous **videos** and **interactivities** are embedded just where you need them, at the point of learning, in your learnON title at www.jacplus.com.au. They will help you to learn the content and concepts covered in this topic.

6.1.1 Introduction

On any cloudless night, a pattern of stars, galaxies and clouds of gas appears to glide across the sky above our heads. Yet against this backdrop, changes are taking place — often hard to see and sometimes spectacular, but always raising questions in our minds about the past and the future. How and when did the universe all begin?

Until almost 400 years ago, most astronomers believed that the Earth was at the centre of the universe and it was surrounded by a 'celestial sphere' on which the stars were attached. The Moon, the Sun and planets all were believed to orbit the Earth. Then, quite quickly, the idea that the Sun was the centre of the universe became accepted. We now know that the Earth is just a tiny part of the solar system, which is a tiny speck in a galaxy known as the Milky Way. The Sun is one of up to 400 billion stars in the Milky Way, and the Milky Way galaxy is one of more than 100 billion galaxies in the universe.

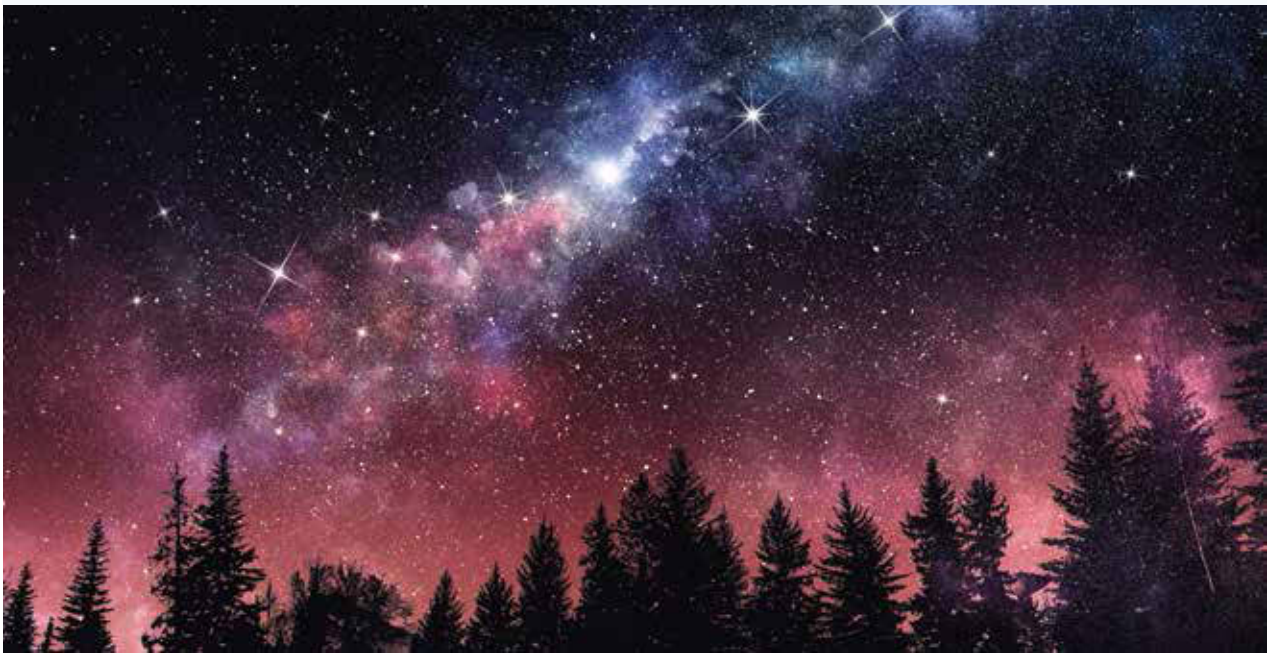

FIGURE 6.1 A beautiful clear night sky with clouds of gas and dense stars

on Resources

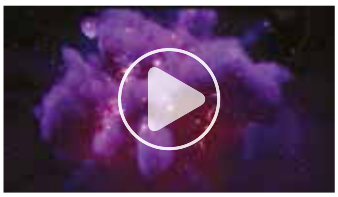

Video eLesson Hubble and the expansion of the universe (eles-1766)

Watch this video to learn about the great discovery of billions of galaxies outside our galaxy by Edwin Hubble. Hubble used the largest telescope of his time, the 250-centimetre Hooker telescope on Mount Wilson in California, to resolve one of the great debates in early twentieth century astronomy.

6.1.2 Think about the universe

1. Where are stars formed?
2. Why do stars appear to be different colours?
3. How old is the universe?
4. How do stars change across their lifetime?
5. What can we actually see from space?
6. The universe may have started with a 'big bang', but how will it end?

6.1.3 Science inquiry

Our knowledge of the universe

Throughout human history, we have looked up at the sky and asked questions about what we saw. What were the bright lights in the sky? What were they made of? How big are those objects? How far away were they? Are other objects up above the Earth that we can't see?

As technology has evolved, the type of information available to us has changed and increased. We still, however, struggle to answer some of these questions and find our place in the universe.

To understand how our knowledge of the universe has evolved:

- Choose an ancient civilisation and research their theories of the universe.
- Consider the technologies available and the information each civilisation had available to them.
- Critique their theories of the universe by considering whether or not the theory explained all the available evidence and presented a coherent explanation of astronomical events.

Use the following questions to guide your research:

- What technology was available to observe the sky?
- What types of measurements could be made? Is this data qualitative or quantitative?
- Where were observations made from? Which part of the Earth? Multiple locations or just one?
- Where and how were observations recorded? Were they available for future generations as primary or secondary sources?
- How does the theory account for each observation? Does the theory make sense in the context of everyday life for these people?

You can research any ancient civilisation for this task, but you may like to consider Aboriginal and Torres Strait Islander traditions, the Incas of Peru, the ancient Egyptians, ancient Chinese societies or the ancient Greeks.

on Resources

eWorkbooks	Topic 6 eWorkbook (ewbk-4580) Student learning matrix (ewbk-4584) Starter activity (ewbk-4582)
Practical investigation eLogbook	Topic 6 Practical investigation eLogbook (elog-0470)
learnon	Access and answer an online Pre-test and receive **immediate corrective feedback** and **fully worked solutions** for all questions.

6.2 Observing the night sky

LEARNING INTENTION

At the end of this subtopic you will be able to describe the relationship between the movement of the Earth and the changing position of stars and constellations in the sky and how centuries of observations of the night sky have changed our ideas of the structure of the universe.

6.2.1 Looking upwards

When you look up into the sky on a clear night, you will see countless specks of light stretching from horizon to horizon.

Looking again later the same night, you should clearly see many of the same recognisable patterns as before, but they will have moved to a different position in the sky. From these simple observations, it is easy to conclude that the sky is a crystal-clear sphere dotted with the tiny lights we call stars. This 'celestial sphere' seems to rotate above our heads, carrying with it the fixed patterns or **constellations** of gleaming stars as a backdrop for the movements of planets, comets and meteors.

What is a light-year?

Distances in space are significantly larger than distances on Earth and, therefore, we need new units to measure distance. A **light-year** is not a measure of time! It's a measure of distance. In one year, light travels a distance of 9 500 000 000 000 or 9.5×10^{12} kilometres. This distance is called a light-year.

Very large numbers are often written using **scientific notation**. This allows us to avoid writing lots of zeros and also makes the numbers easier to read, because the reader does not have to count the zeros. For example, the distance between the Earth and the Sun averages 150 million kilometres. This could be written as 150 000 000 km or, in scientific notation, as 1.5×10^8 km.

One billion is equal to one thousand million; that is, 1 000 000 000 or 10^9.

Some other examples are:

- $45\,000\,000\,000 = 4.5 \times 10^{10}$
- $700\,000\,000\,000\,000\,000 = 7.0 \times 10^{17}$.

6.2.2 Constellations

Ancient astronomers grouped stars according to the shapes they seemed to form. The shapes were usually of gods, animals or familiar objects. The most well-known constellations are the 12 groups we know as the signs of the zodiac. These constellations follow the **ecliptic** and their names include Taurus (the bull), Leo (the lion) and Sagittarius (the archer). You probably know the rest. If not, a discussion with your friends will likely help.

Today, astronomers recognise 88 constellations. When observed from Earth, the stars in each constellation appear to be very close to each other. But the stars that make up constellations can be located at very different distances from Earth. For example, the star Betelgeuse in the Orion constellation is approximately 650 light-years from Earth, whereas the star Bellatrix in the same constellation is about 240 light-years from us.

constellations groups of stars that were given a particular name because of the shape the stars seem to form in the sky when viewed from Earth

light-year the distance travelled by light in one year

scientific notation a way of writing very large or small numbers, using power notation; e.g. 1.5×10^8 km

ecliptic the path that the Sun traces in the sky during the year

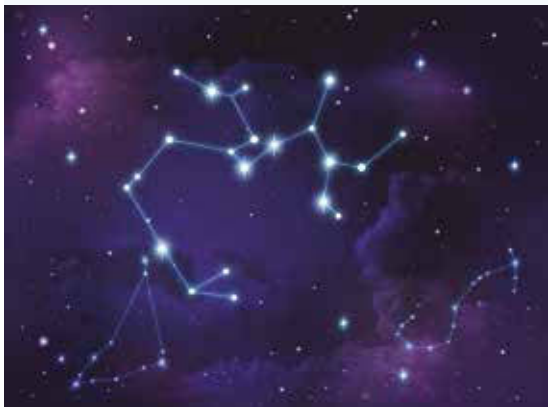

FIGURE 6.2 Sagittarius, one of the constellations of the zodiac, located in the Southern celestial hemisphere

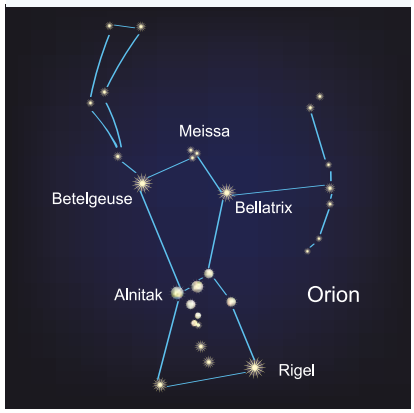

FIGURE 6.3 The constellation Orion, with Betelgeuse and Bellatrix, as seen from Australia

planet large object that orbits a star and does not produce its own light

galaxies very large groups of stars and dust held together by gravity

nebulae clouds of dust and gas that may be pulled together by gravity and heat up to form a star

6.2.3 Constellations 'on the move'

We know now that the celestial sphere proposed by the Greek astronomer Ptolemy in 150 CE was wrong. The apparent motion of the fixed pattern of stars at night, shown in time-lapse photography, is due to the rotation of the Earth.

The apparent change in position of the constellations is due to the Earth's orbit around the Sun. Sky charts, sometimes called sky maps, star maps or star charts, show the position of constellations, stars and the **planets** from different locations for each month of the year.

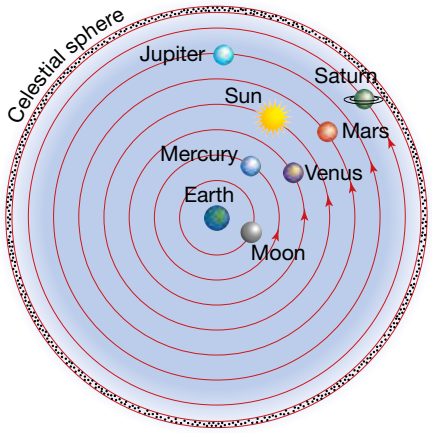

FIGURE 6.4 In 150 AD, the Greek astronomer Ptolemy suggested that the stars were attached to a 'celestial sphere' that rotated above our heads. According to Ptolemy, the Sun, the planets and the Moon also orbited the Earth.

6.2.4 Looking more carefully

The development of the telescope in the sixteenth century allowed Earth-bound astronomers to see objects in the sky with much greater precision than ever before. Observations using telescopes showed that many different types of objects in the sky could be identified. These included single or double stars, groups of stars called **galaxies**, clusters of galaxies, and clouds of gas and dust called **nebulae**.

In 1718, English astronomer Edmond Halley, who is well known for identifying the comet named after him, used his telescope to check three particularly bright stars: Sirius, Procyon and Arcturus. He found that the position of each one relative to surrounding stars was noticeably different from the positions recorded by ancient Greek astronomers centuries before. There were even slight differences between Halley's observations and those of Danish astronomer Tycho Brahe about 150 years earlier. Never again could the stars be described as 'fixed in the heavens'.

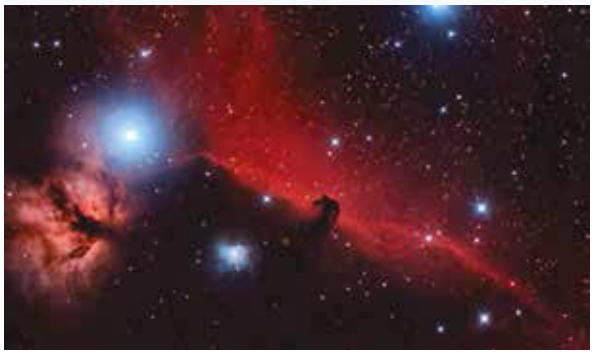

FIGURE 6.5 The Horsehead Nebula in the constellation of Orion. A nebula is a cloud of dust and gas, visible as a glowing or dark shape in the sky against a background of stars.

DISCUSSION

What objects can you see in the night sky? What assumptions did you make about the stars when you were younger? What questions do you have about what we see in the sky at night?

Is it likely that a spacecraft from Earth will ever venture out to planets orbiting the closest stars? Make some calculations to support your answer.

on Resources

Weblink Star maps

Astronomical objects

TABLE 6.1 Descriptions of different astronomical objects

Astronomical object	Description of object
Meteor	A small rock from space that travels through the Earth's atmosphere. It creates a bright trail across the sky.
Planet	A large object that orbits a star. In our solar system, eight planets move across the sky more quickly than the stars and move in straighter lines than the stars.
Single star	A star that is not near any other stars. Our Sun is a single star.
Double star	Two stars that are quite close together and orbit around each other.
Star cluster	A smaller group of stars that are all quite close together and held together by their own gravitational pull.
Galaxy	A big group of stars and the gas, dust and dark matter in between, all held together by gravitational forces.
Galaxy cluster	A group of galaxies that are near each other in space and are held together by gravitational forces.
Nebula	A big cloud of dust or gas in space. Nebulae might be lit up by nearby stars or appear as dark 'shadows' in the sky.
Quasar	A very large, very bright object that looks like a star from the Earth. Quasars are normally found in the centre of a galaxy.
Pulsar	An old star that emits radio waves and is not visible to the naked eye on Earth.
Black hole	A very massive object in space with a gravitational pull that doesn't let light escape from it.

6.2.5 Trying to explain the night sky

Halley's observations raised some new questions about stars. Why should only a few stars move quickly enough for their motion to be noticed? Why do they happen to be among the very brightest stars? Perhaps some stars are closer to Earth than others. Being closer, they would appear brighter than other stars and their motion would be detectable against the backdrop of more distant, and therefore dimmer, stars.

It's all relative

The apparent movement of objects at different distances is due to the actual movement of the observer. It is an effect called **parallax**. In 1837, German astronomer Friedrich Bessel became the first person to provide proof of a

parallax apparent movement of close stars against the background of distant stars when viewed from different positions around the Earth's orbit

parallax effect when observing stars. As the Earth orbits the Sun, the positions of stars change very slightly relative to each other. If all the stars were the same distance from the Earth, this would not happen.

Observations of a stellar parallax effect, as the Earth moves around the Sun, indicate that some stars are relatively close to us while others are much further away. The transparent celestial sphere idea of the past must be banished, replaced by an even more awe-inspiring image — that of star-studded space stretching before us with no known boundary or end.

elog-0472

INVESTIGATION 6.1

The effect of parallax

Aim

To observe the effect of parallax

Materials

- a number of traffic cones (witch's hats)
- pencil and paper

Method

1. Mark a circle on the largest open area in your school to represent Earth's orbit around the Sun.
2. Place a series of traffic cones at different distances from the circle to represent stars nearby and far away.
3. Take a walk around Earth's 'orbit' and, at several different points, sketch the appearance of the 'stars' relative to one another and to even more distant objects such as trees and fence posts.

Results

Your results are your sketches of the 'stars' appearance relative to one another.

Discussion

1. Looking at your sketches, did the positions of the stars relative to one another appear to change as you moved around the orbit?
2. Can you see any difference between the relative movements of the nearby stars and those of the more distant stars?

Conclusion

What conclusions about the effect of parallax can you draw from your observations?

ACTIVITY: Twinkling stars

Fill a glass dish with water. Take a sheet of aluminium foil large enough to cover the base of your dish. Crinkle this into a ball and open it out again. Put this crinkled foil under the glass dish.

Darken the room and shine a line down at an angle into the dish. Stir the water and observe the reflected image. What observations did you make?

on Resources

eWorkbook	Observing stars (ewbk-4585)
Video eLessons	Twinkle, twinkle (eles-0071) Star trails (eles-2724)
assesson	Additional automatically marked question sets

6.2 Exercise

learnON

To answer questions online and to receive **immediate feedback** and **sample responses** for every question, go to your learnON title at www.jacplus.com.au.

Select your pathway

LEVEL 1	LEVEL 2	LEVEL 3
Questions	Questions	Questions
1, 4, 8, 10	2, 3, 5, 6, 11	7, 9, 12, 13

Remember and understand

1. MC Why do stars appear to rotate during the night?
   A. The Sun is rotating.
   B. The Earth is rotating.
   C. The stars are rotating.
   D. The Moon is rotating.
2. MC Why do stars gradually change their position in the night sky throughout the year?
   A. The Earth's position in its orbit around the Sun changes.
   B. Stars are constantly orbiting the Sun.
   C. Stars are getting closer to the Earth.
   D. Stars are getting further away from the Earth.
3. MC What do the constellations of the zodiac have in common?
   A. They are all named after ancient astronomers.
   B. They lie along the ecliptic.
   C. The stars in the constellations of the zodiac are very close to the Earth.
   D. All of the above.
4. Explain constellations and give two examples of these.
5. Explain how the invention of the telescope changed our view of the night sky from Earth.

Apply and analyse

6. Explain what we mean by the term *parallax*.
7. Explain how observations of a stellar parallax effect change our ideas about the universe.
8. Explain why it is easier to observe the night sky in rural areas than in the city.
9. All of the stars in the constellation Orion appear to be the same distance from Earth. Explain how observers on Earth know that they are not.

Evaluate and create

10. Explain why the planets that are visible to the naked eye appear to change position against the fixed patterns of other stars.
11. The estimated distances from Earth to some stars and galaxies are listed in the following table. How long would it take to reach each of them, travelling at the speed of light (about 300 000 km/s)?

TABLE The estimated distances from Earth to some stars and galaxies

Name of star/galaxy	Description	Distance from Earth
Sun	Our own star	1.5×10^{8} km
Proxima Centauri	The closest star after the Sun	4.0×10^{13} km
Centre of Milky Way	Our own galaxy	2.5×10^{17} km
Magellanic Clouds	One of the closest galaxies	1.5×10^{18} km
Andromeda galaxy	One of the closest galaxies	1.4×10^{19} km
Quasars	Very distant objects	1.4×10^{23} km

12.

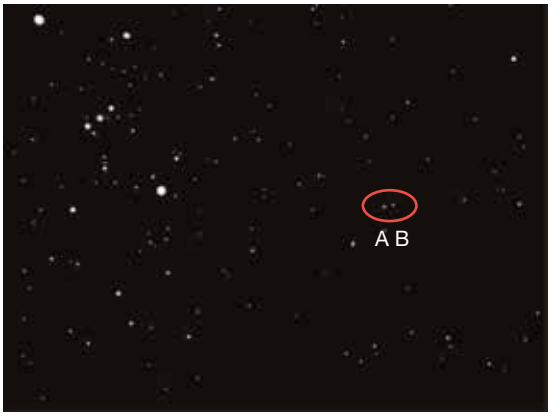

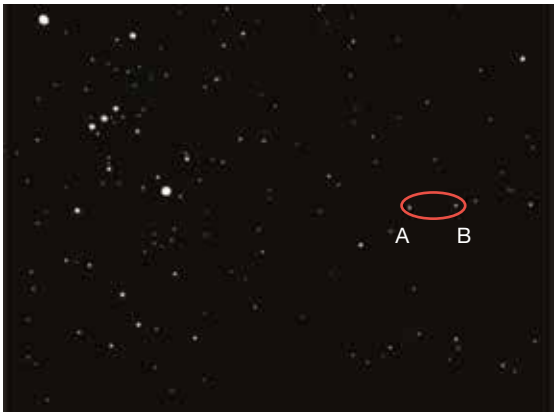

SIS The following figures show two photos of the night sky. Both photos were taken at midnight from the same place in rural Victoria. The left image was taken in January and the right image was taken in July.
   a. Describe the differences between the two images. Are the same stars and constellations visible in both images?
   b. Two stars have been labelled A and B in each photo. Which star is closer to Earth? Explain your answer.

Fully worked solutions and sample responses are available in your digital formats.

6.3 Stars — A life story

LEARNING INTENTION

At the end of this subtopic you will be able to describe different stages of a star's life. You will also be able to explain why all stars don't look alike and how important the mass of a star is in determining its characteristics.

6.3.1 Stars come and go

Movie stars come and go. Some have brief careers while others seem to go on forever. It's much the same with the stars in the sky. Stars come and go — they don't last forever. However, their 'careers' are usually much longer than those of the movie variety.

A star is born

Dust and gas are not evenly distributed in interstellar space. There appear to be currents of denser material swirling throughout the universe. Within these currents, the density sometimes reaches the critical figure of 100 atoms per cubic centimetre.

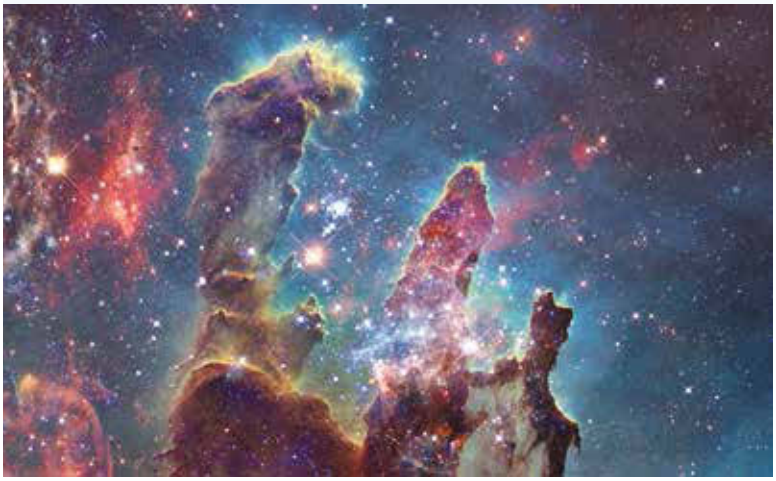

FIGURE 6.6 The 'pillars of creation': these giant, dense clouds of hydrogen gas are stellar nurseries where new stars are born.

At this point, gravity takes hold and the gas and dust begin to collapse, forming a cloud. Such clouds of interstellar matter are called nebulae and are really like star nurseries. The Great Nebula in the constellation of Orion is a nebula large enough to be seen with the naked eye. The collapse continues under the influence of gravity, forming visible globules in the nebula cloud. As the globules collapse further, the formation of any original gas cloud is accelerated. The now dense cloud is known as a **protostar**. At the same time, the increasing pressure causes the temperature to rise. This effect is modelled in investigation 6.2.

elog-0473

INVESTIGATION 6.2

Heat produced by compressing a gas

Aim

To model the generation of heat during the formation of a star

Materials

- a bicycle pump
- a tyre with inner tube

Method

1. Using an energetic pumping action, inflate a tyre with the bicycle pump. Alternatively, just pump the bicycle pump with your finger partially covering the open end so the air does not escape.
2. Now feel the body of the pump.

Results

Make notes about what you observe.

Discussion

Describe the change that has been observed.

Conclusion

How does an increase in air pressure affect the temperature of the surroundings?

Nuclear fusion

The temperature and pressure of the gases in a protostar eventually rise high enough for atomic nuclei to become joined together by a process called **nuclear fusion**. As a result of fusion, two isotopes of hydrogen, deuterium (hydrogen-2) and tritium (hydrogen-3) combine to form helium nuclei, neutrons and vast amounts of energy.

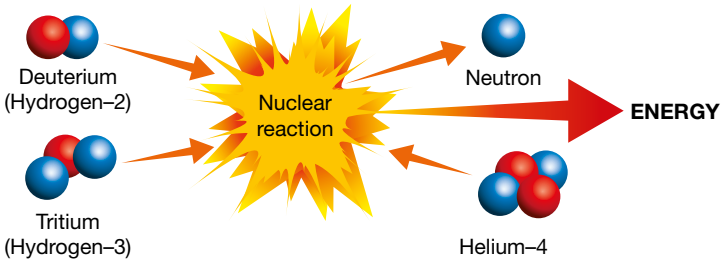

FIGURE 6.7 This nuclear fusion reaction in stars releases vast amounts of energy.

6.3.2 A family of stars

A quick glance around the night sky shows us that stars differ quite noticeably from one another, both in how bright they appear to us and in their colour (see investigation 6.3).

Some of them are relatively close to the Earth, while others are much further away. There are young stars, middle-aged stars like the Sun, old and dying stars, and exploded stars. By collecting details of a wide range of stars, we can trace the various stages of development of both typical and unusual stars.

protostar the final stage of development of a star in which the temperature is not quite high enough for nuclear fusion to occur

nuclear fusion joining together of the nuclei of lighter elements to form another element, with the release of energy

6.3.3 Magnitude

How bright a star appears to us (its **apparent magnitude**) depends on its actual brightness (its **absolute magnitude**) and its distance from Earth. A dim star close to us may appear brighter than a really bright star a long way away. To calculate the absolute magnitude of a star, astronomers must know how far away it is. The colour of a star depends on its surface temperature: red stars are cool, and white and blue stars are hot.

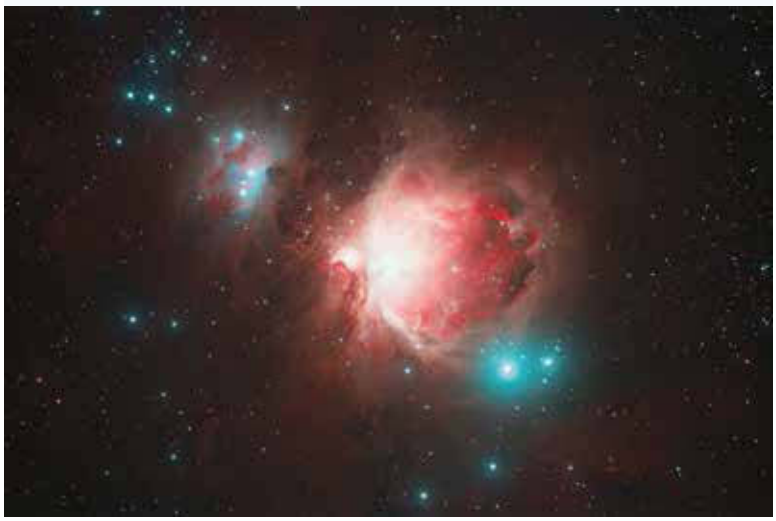

FIGURE 6.8 The Great Nebula of Orion

How bright a star or planet appears as viewed from Earth is measured on a scale of apparent magnitude. This scale currently extends from approximately –30 (the brightest objects in the sky) to around +30 (the dimmest objects in the sky). On this scale, brighter objects have the lowest apparent magnitudes. For example, the Sun has an apparent magnitude of –27. A full moon has an apparent magnitude of approximately –13. The brightest stars have apparent magnitudes between –1 and 1. The weakest objects visible with the naked eye have an apparent magnitude of approximately 6.

The absolute magnitude is a measure of how much light an object emits. The Sun is much smaller than Rigel in Orion and it emits a lot less light. However, it appears brighter to us because it is much closer than Rigel. The Moon emits no light of its own.

Table 6.2 shows some typical values of apparent and absolute magnitudes.

TABLE 6.2 Apparent and absolute magnitudes of stars and constellations

Star and constellation	Apparent magnitude	Absolute magnitude
Sun	–27	+4.7
Sirius (Canis Major)	–1.5	+8.7
Canopus (Carina)	–0.73	–4.6
Alpha Centauri (Centaurus)	–0.33	+4.7
Rigel (Orion)	+0.11	–7.5
Beta Centauri (Centaurus)	+0.60	–5.0
Betelgeuse (Orion)	+0.80	–5.0
Aldebaran (Taurus)	+0.85	–0.3
Alpha Crucis (Southern Cross)	+0.90	–3.9

Colour and brightness

An interesting way of displaying the data collected about stars was developed independently by two astronomers, Ejnar Hertzsprung from Denmark and Henry Norris Russell from America. This method has now been named after both of them. In the Hertzsprung–Russell diagram shown in figure 6.9, the absolute brightness of a star is plotted against its surface temperature, which is deduced from its colour. Blue stars have hotter surface temperatures than red stars.

apparent magnitude brightness of a star as seen from Earth

absolute magnitude actual brightness of a star

When data for many stars are plotted, most of them, including our Sun, fall into what is known as the **main sequence**. The main sequence or central diagonal line of the diagram is where stars spend most of their lives.

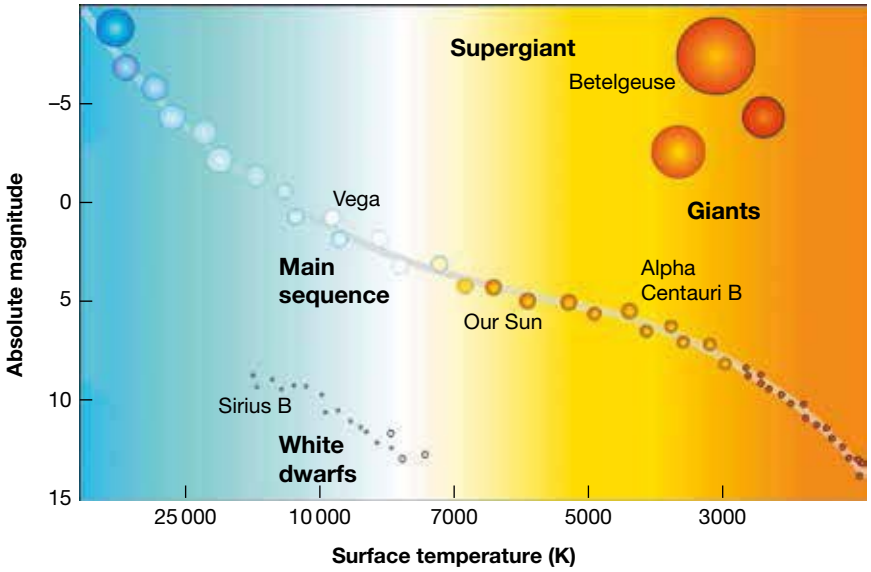

FIGURE 6.9 The Hertzsprung–Russell diagram sorts stars according to their absolute magnitude (or luminosity) and surface temperature.

Astronomers suggest that all stars begin their existence in the main sequence and spend the largest part of their life there. This explains why most of the stars observed at a particular time are found in the main sequence. Exactly where a star is found along the main sequence is determined by its mass. Low-mass stars tend to be cooler and less bright than high-mass stars.

Other types of stars show up very clearly on the Hertzsprung–Russell diagram but in much smaller numbers than in the main sequence. The names of these stars — white dwarfs, red giants, blue giants and supergiants — clearly describe their characteristics. These are normally older stars that are no longer using hydrogen as their main fuel source. The rarer types are stars passing relatively quickly through later stages of development on the way to extinction as their nuclear fuel runs out.

Red giants

In a stable main sequence star, hydrogen is steadily turned into helium by the process of fusion. As helium builds up in the core of the star, the region where energy is produced by the fusion of hydrogen becomes a shell around the core. The shell gradually expands and the star swells to 200 or 300 times its original size, cooling as it does so, to become a **red giant**. This will eventually happen to our Sun, which will grow large enough to swallow up the inner planets, including Earth.

The brightness of many red giants varies greatly because they have become unstable after many millions of years of light. The red giant Mira in the constellation Cetus (the Whale) was the first variable red giant discovered. The brightness of Mira increases and decreases over a huge range in a cycle that averages 320 days. Not surprisingly, it is known as a **pulsating star**. The shorter cycles of some pulsating stars are so predictable that they can be used as reference points to measure vast interstellar distances in the universe.

In the core of a red giant, new fusion processes take place, turning helium into heavier elements such as beryllium, neon and oxygen. This increases the rate of energy production and raises the star's temperature. A sun-like star might shine 100 times more brightly than it did in its stable period as part of the main sequence.

main sequence area on the Hertzsprung–Russell where the majority of stars are plotted that produce energy by fusing hydrogen to form helium

red giant star in the late stage of its life in which helium in its core is fused to form carbon and other heavier elements

pulsating star star that periodically expands due to an increase in core temperature and then cools and contracts under gravity

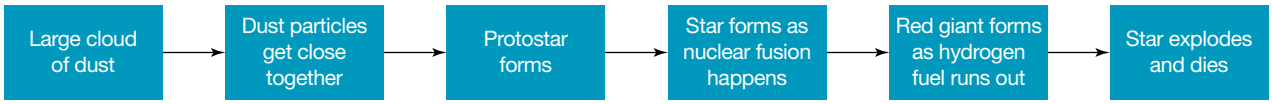

FIGURE 6.10 The lifecycle of a star

elog-0474

INVESTIGATION 6.3

Seeing the colours of stars

Aim

To investigate the relationship between star colour and brightness

Background information

The constellation Orion is visible from every inhabited place on Earth. It is most easily recognised from the line of three stars that represent the hunter's belt. Remember, the constellations were named by observers in the Northern Hemisphere, so to Southern Hemisphere observers the constellations appear upside down. This is why Orion's sword points upwards from the belt when viewed from Australia. This group of stars, making up the sword and the belt, is often known as the Saucepan.

Orion's sword, pointing upwards from the belt, contains a misty patch visible to the naked eye. This is the Orion Nebula, labelled M42 by the astronomer Messier, who prepared a catalogue of such objects in an attempt to prevent observers being distracted by them. Through binoculars, stars can be seen embedded in the gas and dust of the Orion Nebula, and new stars have been seen as they begin to emit light. The Orion Nebula and other similar formations are the birthplaces of the stars.

Materials

- star atlas (optional)
- pair of binoculars (optional)

Method

1. Use the background information provided, a star atlas or an astronomy computer program to help you to find the constellation Orion (the Hunter). Alternatively, find a colour photograph of the constellation Orion. The star α-Orionis (also known as Betelgeuse) is a red giant that has a diameter bigger than Earth's orbit. It appears quite visibly red to the naked eye and this distinctive colour shows up even more clearly through binoculars. The star β-Orionis (also known as Rigel) is 60 000 times as bright as the Sun.
2. Compare the brightness and colours of Betelgeuse and Rigel.

Results

Construct a table to record your results.

Discussion

1. Explain how the colours of Betelgeuse and Rigel compare.
2. Which of Betelgeuse and Rigel appears to be brighter? Relate your observation to table 6.2.

Conclusion

What conclusions can you draw from your investigation regarding the relationship between star colour and brightness? State which of the two stars is cooler.

6.3.4 The death of a star

Eventually, the rapid pulsations lead to the destruction of the star. The nature of its death depends on the size of the star, as illustrated in figure 6.11.

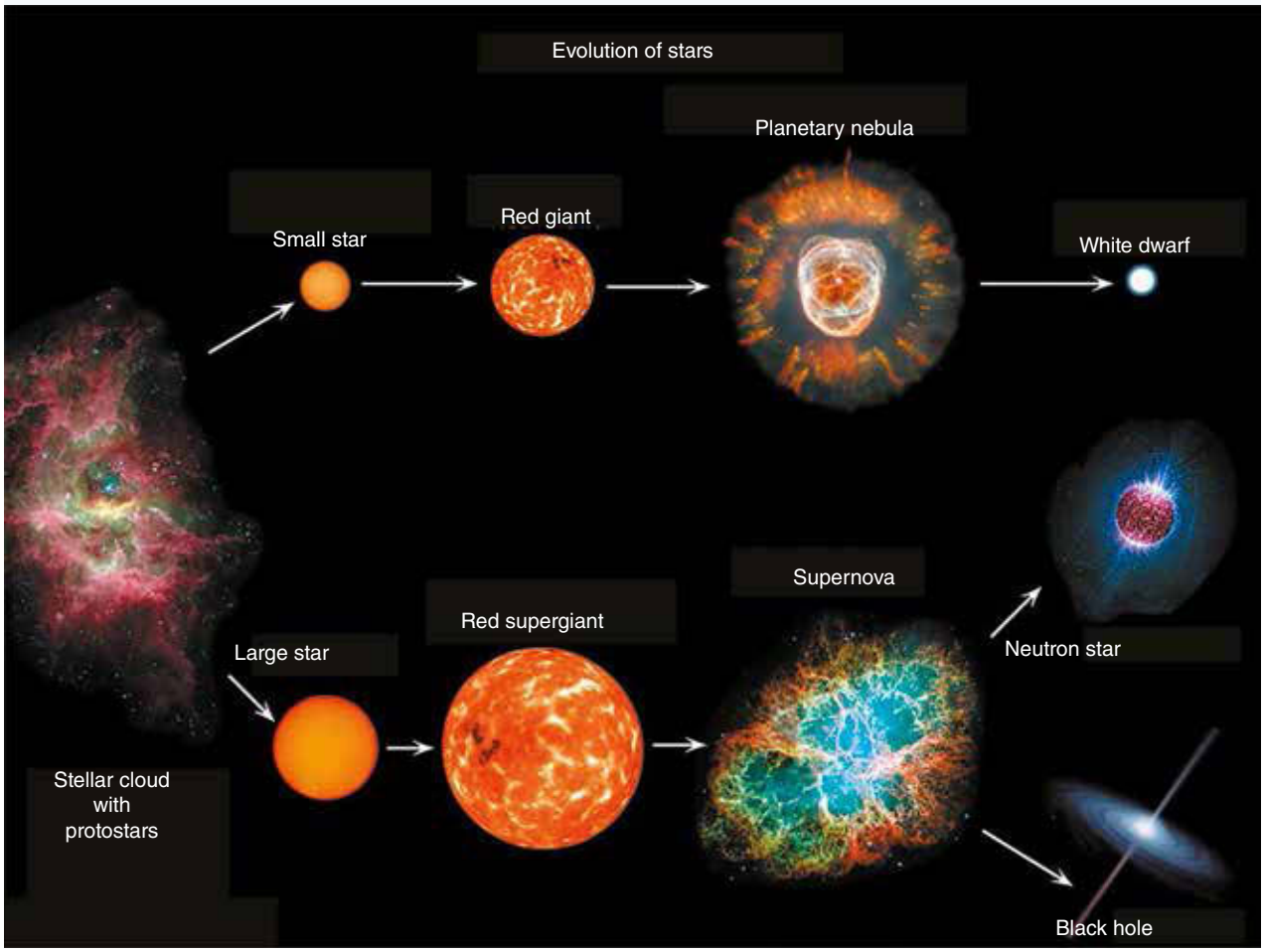

FIGURE 6.11 Large stars follow a different evolutionary sequence to smaller stars like the Sun.

White dwarfs

For stars less than about eight times the mass of our Sun, the destruction begins when the outer layers are thrown off into space and the core flares brightly, forming a ring of expanding gas called a **planetary nebula**. The name *planetary nebula* is misleading because it is not related to planets. But it does have the cloud-like nature of other nebulae. The name came about because astronomers using very early telescopes thought that the clouds resembled the planets Uranus and Neptune.

The star fades to become a **white dwarf**, typically about the size of the Earth but with a very high density and a surface temperature of about 12 000 °C. It then slowly cools, becomes a cold black dwarf and disappears from view.

Coming to a violent end

Stars that are more than about eight times the mass of our Sun come to a much more violent end. They swell into much larger red giants called **supergiants** and blow up in a huge explosion called a **supernova**. The matter making up the star is hurled into space along with huge amounts of energy. A supernova can emit as much energy in a month as the Sun radiates in a million years. Supernova events are very rare, being seen only every 200 to 300 years on average and fading within a few years.

planetary nebula ring of expanding gas caused by the outer layers of a star less than eight times the mass of our sun being thrown off into space

white dwarf the core remaining after a red giant has shed layers of gases

supergiant very large star that is expanding while running out of fuel, and will eventually explode

supernova huge explosion that happens at the end of the life cycle of supergiant stars

They are extremely important in the universe because it is within these violent explosions that the heavy elements such as iron and lead are produced.

What remains of a supernova is extremely dense; the pull of gravity becomes so great that even the protons and electrons in atoms are forced together. They combine to form neutrons, and the resulting solid core is known as a **neutron star**. If the remaining core has a mass more than about three times that of our Sun, the force of gravity is great enough to suck in everything — even light. Such a core becomes a **black hole**.

ACTIVITY: Exploring supernovas

Find out more about the formation and destruction of a supernova. For example, when was the last supernova seen? Can we predict when the next one will be seen?

6.3.5 Galaxies

Stars group together in groups to form galaxies, attracted towards each other by gravitational forces. Our own Sun is one of an estimated 200–400 billion stars in the **Milky Way** galaxy. We think more than 100 billion other galaxies of different sizes and shapes (elliptical, spiral or irregular) are throughout the universe. Each of these galaxies is home to stars at all stages of their life cycles.

The Milky Way galaxy, shown in figure 6.12, is a spiral galaxy. Our solar system is found on the Orion arm of the spiral. Due to the rotation of the galaxy, our solar system orbits the centre of the galaxy at a speed of about 200 kilometres per second.

The nearest galaxy to the Milky Way is the Canis Major Dwarf galaxy, which is around 25 000 light years from the Sun. The closest major galaxy is the Andromeda galaxy, which is 2.54 million light years from the Sun.

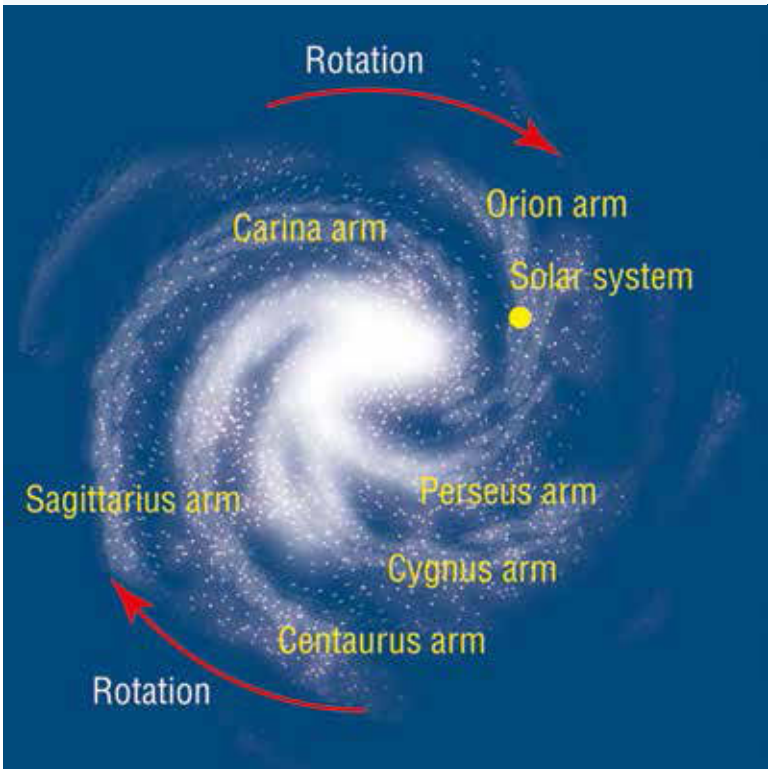

FIGURE 6.12 The Milky Way galaxy

on Resources

eWorkbooks	The brightness of stars (ewbk-4587) Star life cycles (ewbk-4588)
Video eLessons	Biggest bang (eles-1074) Supernova (eles-2032)
Interactivity	Star cycle (int-0679)
assess on	Additional automatically marked question sets

neutron star extremely dense remnants of a supernova in which protons and electrons in atoms are fused to form neutrons

black hole the remains of a star, which forms when the force of gravity of a large neutron star is so great that not even light can escape

Milky Way galaxy that includes our Sun as well as 200–400 billion other stars

6.3 Exercise

learnON

To answer questions online and to receive **immediate feedback** and **sample responses** for every question, go to your learnON title at www.jacplus.com.au.

Select your pathway

LEVEL 1	LEVEL 2	LEVEL 3
Questions	Questions	Questions
1, 2, 6, 10	3, 4, 7, 9, 11	5, 8, 12, 13

Remember and understand

1. MC Are most stars found in the main sequence of the Hertzsprung–Russell diagram?
   - A. Yes; most stars are found in the main sequence and stay there for their lifetime.
   - B. Yes; most stars are found there, but do move from one sequence to another during their lifetime.
   - C. No; most stars are not usually found in the main sequence but may stay there for a small part of their lifetime.
   - D. No; most stars are not found there. Most stars spend the majority of their lives outside the main sequence.
2. MC To which group of stars shown on the Hertzsprung–Russell diagram does the Sun belong?
   - A. Giants
   - B. Supergiants
   - C. White dwarfs
   - D. The main sequence
3. Explain how a red giant becomes a white dwarf.
4. Explain why the term *planetary nebula* is a misleading way to describe the ring of expanding gas thrown out by a red giant during its transformation into a white dwarf.
5. Explain how galaxies are formed.
6. MC In which galaxy can the Earth and the rest of our solar system be found?
   - A. Milky Way
   - B. Centaurus
   - C. Orion
   - D. Moro

Apply and analyse

7. Explain why nebulae are often referred to as star nurseries.
8. Complete the following paragraph by filling in the missing words:
   Deuterium and tritium, both _____ of _____, combine in nuclear _____ reactions in stars. Deuterium has one _____ and one _____, giving it an atomic mass of _____ Tritrium has one _____ and two _____ in its _____, giving it an atomic mass of _____.
9. Is it likely that our own star, the Sun, will become a supernova? Explain your answer.
10. What would the night sky look like if you had eyes that could see like the Hubble Space Telescope?

Evaluate and create

11. The following table lists information about three bright stars.
    - a. Which star has the greatest actual brightness?
    - b. Which star is the faintest as seen from Earth?

TABLE The apparent and absolute magnitudes of three stars

Star	Apparent magnitude	Absolute magnitude
Rigel	0.11	–7.5
Aldebaran	0.86	–0.3
Canopus	–0.73	–4.6

12. SIS Using the Hertzsprung-Russell diagram shown in figure 6.9, answer the following questions.
    - a. Estimate the surface temperature of Alpha Centauri B.
    - b. Give the absolute magnitude of Vega.
    - c. Can this diagram be used to determine whether Vega is brighter than alpha Centauri B when viewed from the surface of the Earth? Explain your answer.

13. SIS The following table shows the surface temperature and absolute magnitudes for some stars. Plot these on a Hertzsprung Russell diagram to determine whether or not they are located on the main sequence.

TABLE The surface temperature and absolute magnitudes for three stars

Star	Surface temperature (K)	Absolute magnitude
Procyon A	6600	2.6
Barnard's Star	2800	13.2
Eridani B	10 000	11.1

Fully worked solutions and sample responses are available in your digital formats.

6.4 The changing universe

LEARNING INTENTION

At the end of this subtopic you will be able to explain the expansion of the universe using different sources of evidence.

6.4.1 The spectra of stars

When the **spectrum** of light from a star is analysed, some dark lines are observed (see figure 6.13). These correspond to colours of light that have been absorbed by substances in the star. Different substances absorb different colours of light. By identifying the **wavelengths** of the colours missing from the spectrum, astronomers can find out which elements are present in the star.

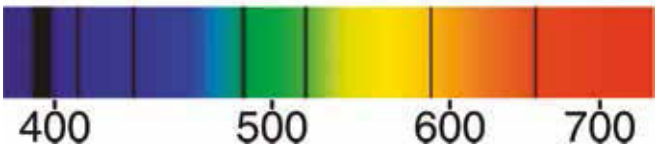

FIGURE 6.13 The spectrum of white light from a nearby star. The black lines show which colours have been absorbed by elements in the star. The numbers indicate the wavelength of the light in nanometres.

In many cases, missing colours in the spectra of stars are shifted from their expected positions. A shift to lower or 'redder' frequencies is called a **redshift** and results from a star's movement away from the Earth. A shift to higher or 'bluer' frequencies is called a **blueshift** and is caused by a star's movement towards the Earth.

Nearby objects show a range of shifts. Some stars, like Sirius (the Dog star), are moving away from us and others are moving slowly towards us. Some even show alternate red and blue shifts in step with changes in brightness, suggesting that these stars have an invisible dark companion orbiting them. The brightness is reduced as the circling star passes between us and the main star, while the shift is caused by the main star moving in response to the gravitational pull of its dark companion.

spectrum light from a source separated out into the sequence of colours, showing the different frequencies

wavelengths invisible radiation similar to light but with a slightly higher frequency and more energy

redshift shift of lines of a spectral pattern towards the red end when the source is moving away from the observer

blueshift shift of lines of a spectral pattern towards the blue end when a light source is moving rapidly towards the observer

6.4.2 Retreating galaxies

A relatively small number of galaxies, including the nearby Andromeda galaxy, are moving towards the Earth, but the majority of galaxies are moving away from us at a considerable speed. Even more extraordinary is the relationship between the size

of the red shift and the distance from Earth. This was first investigated by the astronomer Edwin Hubble and is now referred to as Hubble's law. The law was proposed in 1929 and it states that the further away a galaxy is, the greater its red shift and so the faster it is moving away from us.

While this finding appears to put the Earth in a very special position at the centre of a rapidly expanding universe, it is in fact an illusion. Observers anywhere in the universe will see the surrounding galaxies moving away from them at a speed that is consistent with Hubble's law.

6.4.3 The expanding universe

Scientists explain the movement of most objects away from others in the universe by using the expansion of space (see figure 6.14). Empty space in the universe is getting bigger, increasing the distance between objects. This is similar to the surface of a balloon increasing in size as it is being blown up. The further apart two objects are, the more empty space there is between them, so the faster they are moving apart.

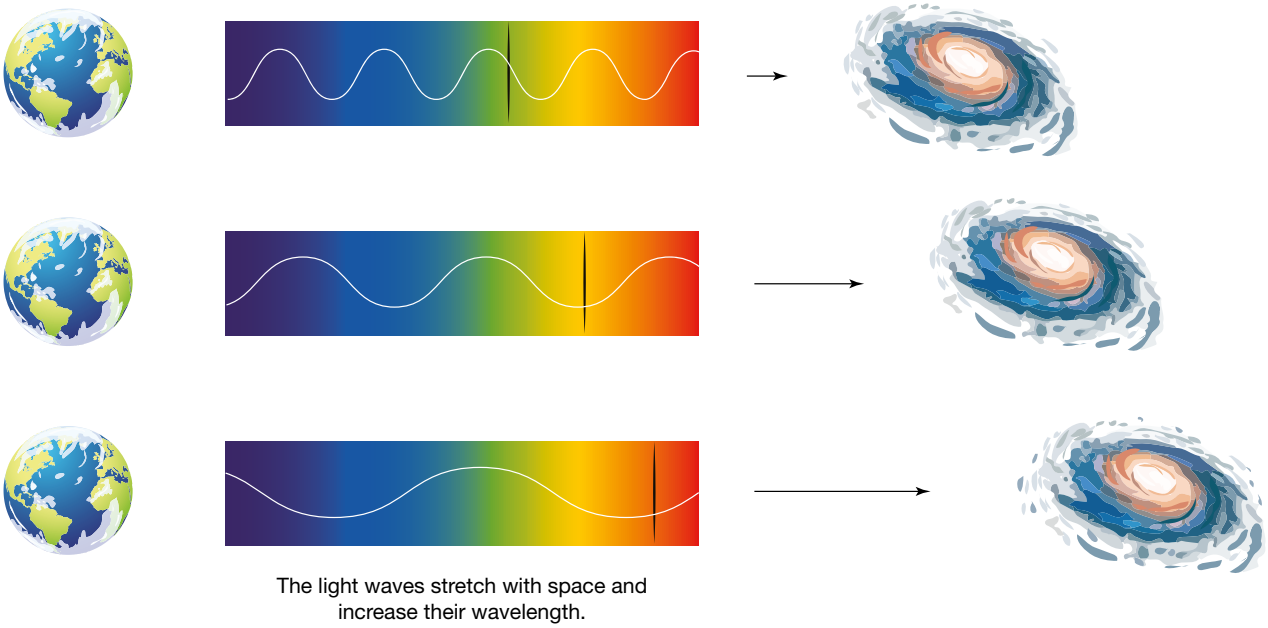

FIGURE 6.14 Expansion of space explains redshift. Any light waves passing through the expanding space increase their wavelengths and become more 'red'.

This expansion can be prevented by the force of gravity. The gravitational pull of the Earth prevents it getting larger. Similarly, the gravitational pull of the Sun prevents the solar system from getting larger. At the edge of the solar system, our galaxy's gravitational forces prevent the galaxy from getting larger. The expansion can only happen in outer space, far away from objects.

Light from stars travels through empty space to reach the Earth. Light waves do not have mass and cannot prevent the expansion of space. Instead, the light waves stretch with space and increase their wavelength. This causes redshift: longer wavelengths are closer to the red end of the electromagnetic spectrum.

Light from some parts of the universe will never reach Earth due to the expansion of the universe, so we may never know how large the universe is.

DISCUSSION

When we view the universe, we are looking back in time because it takes years for the light from nearby stars to reach Earth. How useful is this historical information? Can scientists make predictions about the future of the universe using information from the past?

elog-0478

INVESTIGATION 6.4

Redshift of light

Aim

To observe the effect of the expansion of space on light waves

Materials

- a large, thick elastic band
- a ruler a texta or marker
- a pair of scissors
- a partner

Method

1. Cut the elastic band to create one long piece of rubber
2.

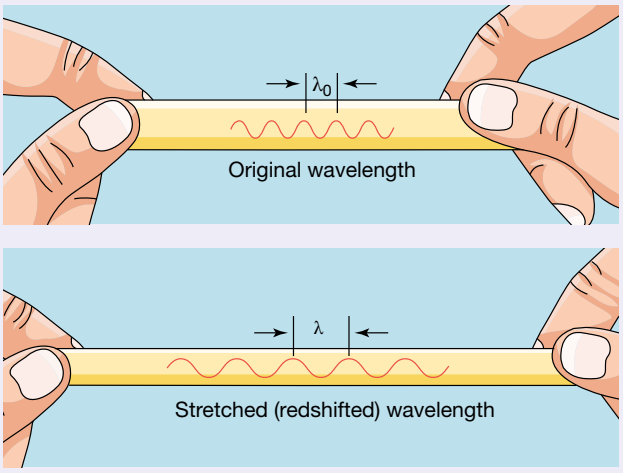

Draw a light wave on the elastic band, use the whole length of the elastic band (as shown in the figure).
3. Choose two points on the light wave, and label them A and B.
4. Label the start of the wave, 'X' and the end of the wave, 'Y'.
5. Measure the distance between X and A, X and B, and X and Y.
6. Stretch the elastic band a short distance and repeat your measurements.
7. Stretch the elastic band as far as you can and repeat your measurements.

Results

Construct a table to record your measurements.

Discussion

1. Explain which distance, XA, XB or XY, increased the most when you stretched the elastic band a short distance. Was it the same when you stretched the elastic band as far as you could?
2. Draw a labelled and to scale diagram showing the results of your experiment. Use the diagram to explain why light waves are redshifted.
3. The same experiment can be done on the surface of a balloon. Describe the steps you would need to take to ensure you obtained reliable results on a curved surface.

Conclusion

If you had drawn a shorter wave on your elastic band at the start of the experiment, would you have obtained the same trend in your results? Explain.

on Resources

eWorkbook	The expanding universe (ewbk-4591)
Video eLesson	The expanding universe (eles-0038)
Interactivities	Shifting spectral lines (int-0678) Expansion of the universe (int-0057)
assess on	Additional automatically marked question sets

6.4 Exercise

learnON

To answer questions online and to receive **immediate feedback** and **sample responses** for every question, go to your learnON title at www.jacplus.com.au.

Select your pathway

LEVEL 1	LEVEL 2	LEVEL 3
Questions 2, 3, 6	Questions 1, 4, 5	Questions 7, 8

Remember and understand

1. Explain why there are black lines in the spectra of the light emitted by stars.
2. State which colour of light has the higher frequency — red or blue.
3. What is a redshift?
4. Describe Hubble's law.

Apply and analyse

5. Complete the following passage.
   The light from a star is often analysed by its _____ instead of its _____ . Long _____ correspond to low _____ and short _____ correspond to high _____ . The spectrum of colours emitted by excited atoms of _____ on Earth contains the wavelength _____ . This same wavelength is observed in the spectrum of light from the bright star _____ . Vega is moving _____ from Earth.
6. The most distant objects in the universe are estimated to be about 14 billion light-years from Earth. Explain why the age of the universe is thought to be at least 14 billion years.

Evaluate and create

7. SIS Referring back to the diagram of the Milky Way in figure 6.12 (subtopic 6.3), would light from the stars in the Sagittarius arm of the Milky Way display redshift or blueshift? Explain your answer.
8. SIS To investigate the expansion of space, you conduct an experiment. You draw some stars on the surface of a balloon and measure the distance between them and the Earth before you blow up the balloon and after blowing up the balloon. The results from your experiment are shown in the following table.

TABLE The modelled distance between the stars and the Earth

Star	Initial distance (cm)	Final distance (cm)	Difference in distance (cm)
A	0.92	2.3	1.38
B	1.44	3.6	2.16
C	1.56	3.9	2.34
D	1.80	4.5	2.70
E	2.04	5.1	3.06
F	3.12	7.8	4.68
G	3.28	8.2	4.92

   a. Use this information to draw a graph of your results. Put the 'Final distance' of the star from Earth on the *x*-axis and the difference in distance on the *y*-axis of your graph.
   b. What shape is your graph? Draw in a line of best fit.
   c. Describe the trend in your graph.
   d. If an extra star had been drawn on the balloon, star H, which was located 6 cm from the Earth after the balloon was inflated, how far would you expect this star to have travelled from its initial position?

Fully worked solutions and sample responses are available in your digital formats.

6.5 How it all began

LEARNING INTENTION

At the end of this subtopic you will be able to describe current theories of the universe and explain the evidence that supports these theories.

6.5.1 Was there a beginning?

When and how did the universe begin? Was there a beginning? Perhaps it was always there. If there was a beginning, will there be an end? The study of the answers to these questions is called **cosmology**.

Following Edwin Hubble's discoveries about the expanding universe, two major theories about the beginning of the universe became popular — the **Big Bang theory** and the **Steady State theory**.

ACTIVITY: The Big Bang or Steady State

Create a poster or a PowerPoint presentation comparing the Big Bang theory and Steady State theory.

You should ensure that you include the following:

- the history of both theories
- the evidence of both theories
- information about why the Big Bang theory is more commonly accepted.

6.5.2 The Big Bang

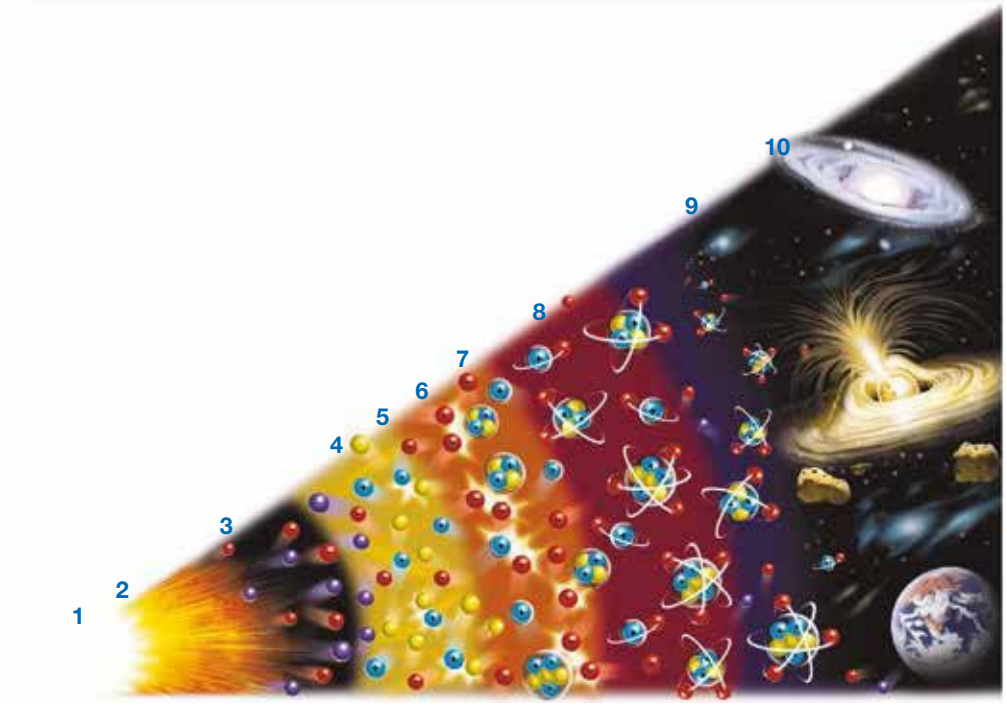

FIGURE 6.15 From the 'big bang' to one billion years old: the universe's formation according to the Big Bang theory

According to the most commonly accepted theory among cosmologists, the universe began about 15 billion years ago with a 'big bang'. This is shown in figure 6.15.

cosmology the study of the beginning and end of the universe

Big Bang theory a theory which states that the universe began about 15 billion years ago with the explosive expansion of a singularity

Steady State theory a theory which states that there was no beginning to the universe and that the universe does not change in appearance

The stages in the formation of the universe through the Big Bang theory

The stages of the Big Bang (as shown in figure 6.15) can be summarised as follows.

1. **The Big Bang ($t = 0$)**
   It's hard to imagine, but at this moment there was no space and no time. All that existed was energy, which was concentrated into a single point called a **singularity**.
2. **One ten million trillion trillion trillionths of a second later $t = +\frac{1}{1^{43}}$ s**

   Time and space had begun. Space was expanding quickly and the temperature was about 100 million trillion trillion degrees Celsius. (The current core temperature of the Sun is 15 million degrees Celsius.)
3. **One ten billion trillion trillionths of a second after the Big Bang $t = +\frac{1}{1^{34}}$ s**

   The universe had expanded to about the size of a pea. Matter in the form of tiny particles such as electrons and **positrons** (positively charged electrons) had formed. Particles collided with each other, releasing huge amounts of energy in the form of light. Until this moment there was no light.
4. **One ten thousandth of a second after the Big Bang $t = +\frac{1}{10^4}$ s**

   Protons and neutrons had formed as a result of collisions between smaller particles. The universe was very bright because light was trapped as it was continually being reflected by particles.
5. **One hundredth of a second after the Big Bang $t = +\frac{1}{100}$ s**

   The universe was still expanding and cooling rapidly. It had grown to the same size as our solar system, but there was still no such thing as an atom.
6. **One second after the Big Bang ($t = +1$ s)**
   The universe was probably more than a trillion trillion kilometres across. It had cooled to about ten billion degrees Celsius.
7. **Five minutes after the Big Bang ($t = +5$ min)**
   The nuclei of hydrogen, helium and lithium had formed among a sea of electrons.
8. **Three hundred thousand years after the Big Bang ($t = +300\ 000$ years)**
   The universe was about one thousandth of its current size. It had cooled to about 3000 °C. Electrons had slowed down enough to be captured by the nuclei of hydrogen, helium and lithium, forming the first atoms. There was now enough empty space in the universe to allow light to escape to the outer edges. For the first time, the universe was dark.
9. **Two hundred million years after the Big Bang ($t = +200\ 000\ 000$ years)**
   The first stars had appeared as gravity pulled atoms of hydrogen, helium and lithium together. **Nuclear reactions** took place inside the stars, causing the nuclei of the atoms to fuse together to form heavier nuclei. Around some of the newly forming stars, swirling clouds of matter cooled and formed clumps. This is how planets began to form.
10. **One billion years after the Big Bang ($t = +1\ 000\ 000\ 000$ years)**
    The universe was beginning to become a little 'lumpy'. The force of gravity was stronger in 'lumpier' regions pulling even more matter towards these areas, causing the first galaxies to form.

ACTIVITY: The first second

In your own words, write an account (about 200 words) of the first second after the Big Bang.

You may wish to include diagrams to show each stage.

singularity a single point of immense energy present at the time of the Big Bang

positrons positively charged electrons

nuclear reactions reactions involving the breaking of bonds between the particles (protons and neutrons) inside the nuclei of atoms

The Einstein connection

The Big Bang theory would not make any sense at all if it were not for Albert Einstein's famous equation. How could matter be created from nothing? Well, the singularity before the Big Bang was not 'nothing'. It was a huge amount of energy (with no mass) concentrated into a tiny, tiny point.

Einstein proposed that energy could be changed into matter. His equation $E = mc^2$ describes the change. Einstein's equation also describes how matter can be changed into energy. That is what happens in nuclear power stations, nuclear weapons and stars.

6.5.3 The Steady State theory

According to the Steady State theory, which was proposed in 1948, there was no beginning of the universe. It was always there. The galaxies are continually moving away from each other. In the extra space left between the galaxies, new stars and galaxies are created. These new stars and galaxies replace those that move away, so that the universe always looks the same.

6.5.4 The great debate

A huge debate between those who supported the Steady State theory and those who supported the Big Bang theory raged from 1948 until 1965. During that period, the evidence supporting the Big Bang theory grew.

The red shift

The red shift provides evidence for an expanding universe. This evidence supports the Big Bang theory and causes problems for those supporting the Steady State theory. A steady-state universe could expand only if new stars and galaxies replaced those that moved away. There is no way to explain how these new stars and galaxies could be created from nothing. Apart from that, these young stars and galaxies have not been found by astronomers.

The elements

The amounts of hydrogen and helium in the universe support the Big Bang theory. According to the Steady State theory, the only way that helium is produced is by the nuclear reactions taking place in stars. About 8.7 per cent of the atoms in the universe are helium. This is far more than could be produced by the stars alone. The percentage of helium atoms can, however, be explained by their creation as a result of the Big Bang.

The cosmic microwave background radiation

When George Gamow and Ralph Alpher proposed their version of the Big Bang theory in 1948, they calculated that the universe would now, about 15 billion years after creation, have a temperature of 2.7 °C above **absolute zero**. That's –270 °C. Anything with a temperature above absolute zero emits radiation. The nature of the radiation depends on the temperature. Gamow predicted that, because of its temperature, the universe would be emitting an 'afterglow' of radiation. This afterglow became known as cosmic microwave background radiation.

This radiation was discovered by accident in 1965. Engineers trying to track communications satellites picked up a consistent radio noise that they couldn't get rid of. The noise wasn't coming from anywhere on Earth, because it was coming from all directions. It was the cosmic microwave background radiation predicted by Gamow. Its discovery put an end to the Steady State theory, leaving the Big Bang theory as the only theory supported by evidence currently available. Even Fred Hoyle, who had ridiculed the idea of a 'big bang', admitted that the evidence seemed to favour the Big Bang theory.

absolute zero temperature at which the particles that make up an object or substance have no kinetic energy, approximately –273.15 °C

SCIENCE AS A HUMAN ENDEAVOUR: Origins of the Big Bang theory

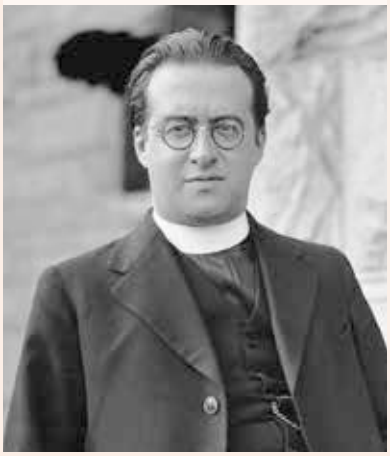

FIGURE 6.16 Georges Lemaitre

The Big Bang theory was first proposed in 1927 by Georges Lemaitre, a Catholic priest from Belgium. But it wasn't called the 'Big Bang theory' then. Ironically, the name 'big bang' was invented by Fred Hoyle, one of the developers of the Steady State theory. He used the name to try to ridicule the cosmologists who proposed the Big Bang theory.

In 1929, Edwin Hubble's observations and law provided convincing evidence to support Lemaitre's proposal. In 1933, Lemaitre presented the details of his theory to an audience of scientists in California. Albert Einstein, by then recognised as one of the greatest scientists of all time, was in the audience. At the end of Lemaitre's presentation, Einstein stood, applauded and announced, 'That was the most beautiful and satisfactory explanation of creation that I have ever heard'.

6.5.5 Mapping the universe

In 1989, a satellite named COBE (COsmic Background Explorer) was put into orbit around Earth to accurately measure the background radiation and temperature of the universe. COBE could detect variations as small as 0.000 03 °C. As predicted by Gamow, it detected an average temperature of –270 °C.

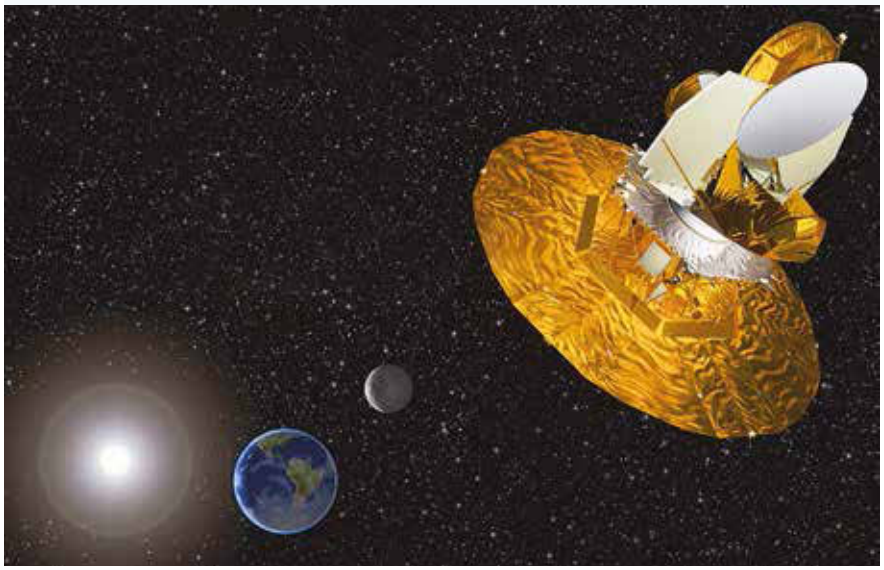

FIGURE 6.17 The Wilkinson Microwave Anisotropy Probe (WMAP) was sent to find out how the universe began and predict what will happen in the future.

In 2001, a probe called WMAP (Wilkinson Microwave Anisotropy Probe) was sent into orbit around Earth at a much greater distance to gather even more accurate data, detecting temperatures within a millionth of a degree. WMAP's first images were released by NASA in February 2003. This is shown in figure 6.17.

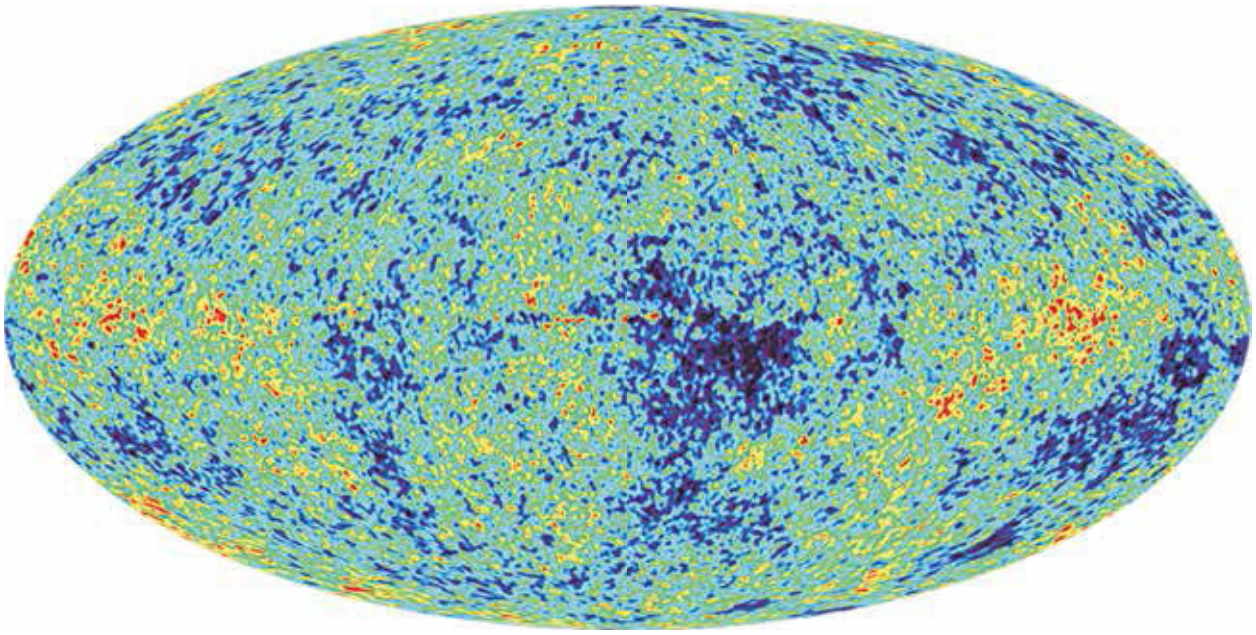

FIGURE 6.18 WMAP image of cosmic microwave background radiation

The computer-enhanced image of cosmic microwave background radiation shown in figure 6.18 was produced by the WMAP mission. The background radiation detected was released only 380 000 years after the Big Bang — the first radiation to escape. The image shows how the temperature varied across the universe as it was 380 000 years after the Big Bang. The blue parts of the map are the cooler regions. These regions were cool enough for atoms, and eventually galaxies, to form. The red parts are warmer regions. The map shows that galaxies are not evenly spread throughout the universe. They support the theory of an expanding universe that began with a big bang.

6.5.6 Will it ever end?

Will the expansion of the universe continue forever? If the universe does stop expanding, what will happen to it? Several competing theories offer answers to these questions. One theory suggests not enough mass exists in the universe for gravity to be able to pull it all back, so it will continue to expand forever. Other theories suggest that the universe will eventually end. According to these theories, the end will come when:

- the universe snaps back onto itself in a 'big crunch' (the **Big Crunch theory**). If this happens, the end result will be a single point — singularity. Some cosmologists believe that the big crunch will be followed by another big bang.
- the expansion of the universe continues and stars use up their fuel and burn out, causing planets to freeze (the **Big Chill theory**). The universe would then consist of scattered particles that never meet again.
- the universe rips itself apart violently as a result of expanding at an increasing speed (the **Big Rip theory**). According to this theory, the end of the universe will also be the end of time itself.

DISCUSSION

Which of the three theories about the end of the universe do you think is the most likely to be correct? Give reasons for your answer.

on Resources

eWorkbook	The Big Bang (ewbk-4592)
Video eLesson	Entropy: Is the end of the universe nearer than we thought? (eles-1073)
Weblink	How will the universe end, and could anything survive?
assesson	Additional automatically marked question sets

Big Crunch theory a theory which proposes that the universe will snap back on itself resulting in another singularity

Big Chill theory a theory which proposes that the expansion of the universe will continue indefinitely until stars use up their fuel and burn out

Big Rip theory a theory which proposes that the universe will rip itself apart due to accelerating expansion

6.5 Exercise

learnON

To answer questions online and to receive **immediate feedback** and **sample responses** for every question, go to your learnON title at www.jacplus.com.au.

Select your pathway

LEVEL 1	LEVEL 2	LEVEL 3
Questions	Questions	Questions
1, 2, 5, 7, 11	3, 6, 8, 10, 12	4, 9, 13, 14, 15

Remember and understand

1. MC What is the science of cosmology?
   - A. A theory which states that the universe began about 15 billion years ago with the explosive expansion of a singularity
   - B. The study of the way that the universe changes
   - C. The study of a single point of immense energy present at the time of the Big Bang
   - D. A theory which proposes that the expansion of the universe will continue indefinitely until stars use up their fuel and burn out
2. MC How old is the universe believed to be?
   - A. Approximately 15 billion years
   - B. Approximately 15 million years
   - C. Approximately 150 billion years
   - D. Approximately 150 million years
3. MC According to the Big Bang theory, what was present at the time the universe began?
   - A. Matter in the form of tiny particles such as electrons and positrons about the size of a pea
   - B. A single atom
   - C. Nothing
   - D. A single point called a singularity
4. Complete the following statement: WMAP is able to provide a picture of the universe as it was_____ years after the Big Bang. Before that time, _____ (and other _____ radiation) was not escaping from the universe. _____ from before that time could not have been detected.

Apply and analyse

5. Explain when galaxies began to form.
6. Explain the link between Einstein's famous equation $E = mc^2$ and the Big Bang theory.
7. Describe the two theories about the 'beginning' of the universe.
8. How did the Steady State theory explain that the universe was expanding, yet remained the same?
9. What evidence put an end to the Steady State theory?
10. Describe three major pieces of evidence that supported the Big Bang theory.
11. Name and describe three theories about how the universe might end.

Evaluate and create

12. Predict what would have happened to the universe if, one million years after the Big Bang, the matter in it was perfectly evenly distributed and not moving.
13. Explain why neutral atoms were not likely to form during the first five minutes after the Big Bang. Justify your response.
14. Explain why scientists go through the expense of measuring background radiation with a satellite or space probe when it could be done from Earth.
15. Draw flowcharts to describe:
    - a. the Big Bang theory
    - b. how cycles in the Big Bang and Big Crunch theories might work together.

Fully worked solutions and sample responses are available in your digital formats.

6.6 Eyes on the universe

LEARNING INTENTION

At the end of this subtopic you will be able to describe how advances in technology have enabled scientists to improve their theories of the universe.

Science as a human endeavour

6.6.1 Looking with radio waves

For hundreds of years, optical telescopes have been used to observe what lies beyond the solar system. To find out what's in deep space, in the most distant parts of the universe, observing visible light is not enough. We rely on other parts of the electromagnetic spectrum.

Until the accidental discovery in 1931 that stars emitted radio waves as well as light, the only way to observe distant stars and galaxies was with light telescopes. Like light and other forms of **electromagnetic radiation**, radio waves travel through space at a speed of 300 000 kilometres per second. Radio waves from deep in space are collected by huge dishes and reflected towards a central antenna. The waves are then analysed by a computer, which produces an image that we can see.

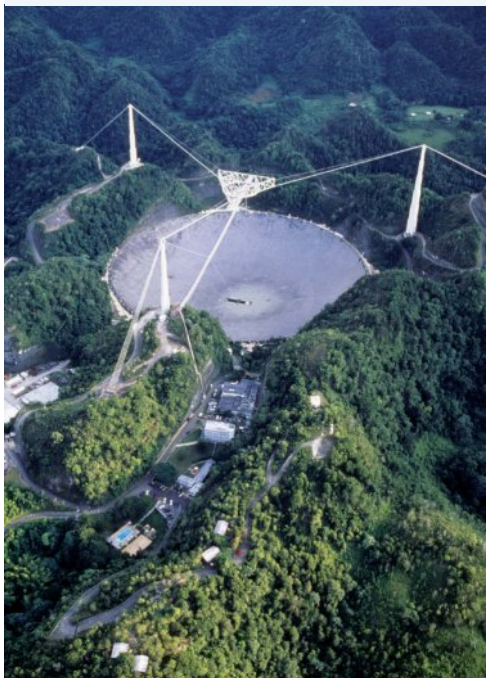

FIGURE 6.19 The Arecibo dish in Puerto Rico was the largest single radio telescope in the world. It is 305 metres across.

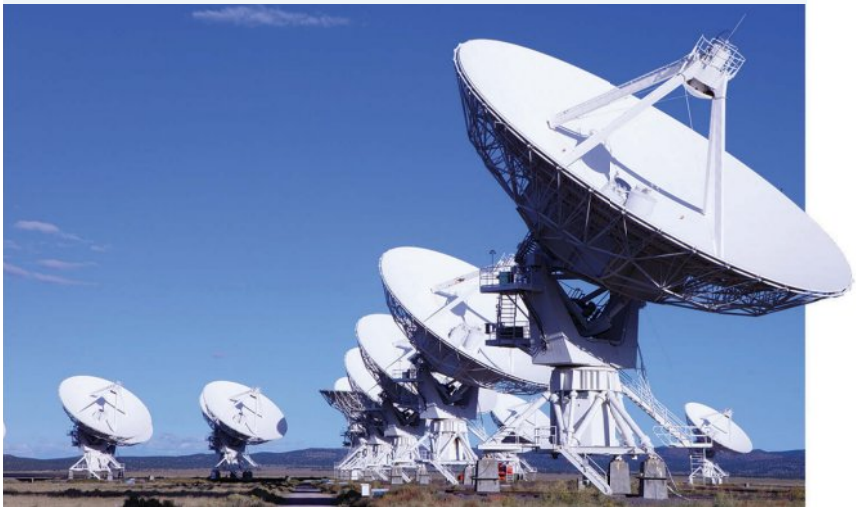

FIGURE 6.20 The Very Large Array in New Mexico consists of 27 dishes, each with a diameter of 25 metres, arranged in a Y shape.

Radio telescopes can detect tiny amounts of energy. In fact, the total amount of energy detected in ten years by even the largest radio telescopes would light a torch globe for only a fraction of a second. They can detect signals from much further away than light telescopes. Figures 6.19 and 6.20 show two radio telescopes in Puerto Rico and New Mexico respectively.

Unlike light waves, radio waves can travel through clouds in the Earth's atmosphere, and can be viewed in daylight as well as at night. Radio waves also pass through clouds of dust and gas in deep space.

electromagnetic radiation waves produced by the acceleration of an electric charge and that have an electric field and a magnetic field at right angles to each other

radio telescope a telescope that can detect radio waves from distant objects

Learning from radio waves

As well as telling us about the size, shape and movement of every type of star (from our own Sun to stars at the outer edges of the universe), radio telescopes reveal information about a star's temperature and the substances from which it is made. Radio telescopes can work out what a star is made up of by using the fact that different elements emit different frequencies of radio waves.

Radio waves have, among other things, allowed us to:

- analyse the distribution of stars in the sky
- discover **quasars**, which, before 1960, were believed to be normal stars. They are like stars, but emit a lot more radiation and are travelling away from us at huge speeds. Quasars are believed to be the most distant objects in the universe.
- discover **pulsars**, which are huge stars that have collapsed, emitting radio waves. Because pulsars spin rapidly — a bit like a lighthouse — the radio waves reach the Earth as radio pulses.

quasars one of many extremely distant, very massive sources of high-energy radio-frequency electromagnetic radiation, of unknown structure

pulsars a spinning neutron star that can be detected using radio telescopes

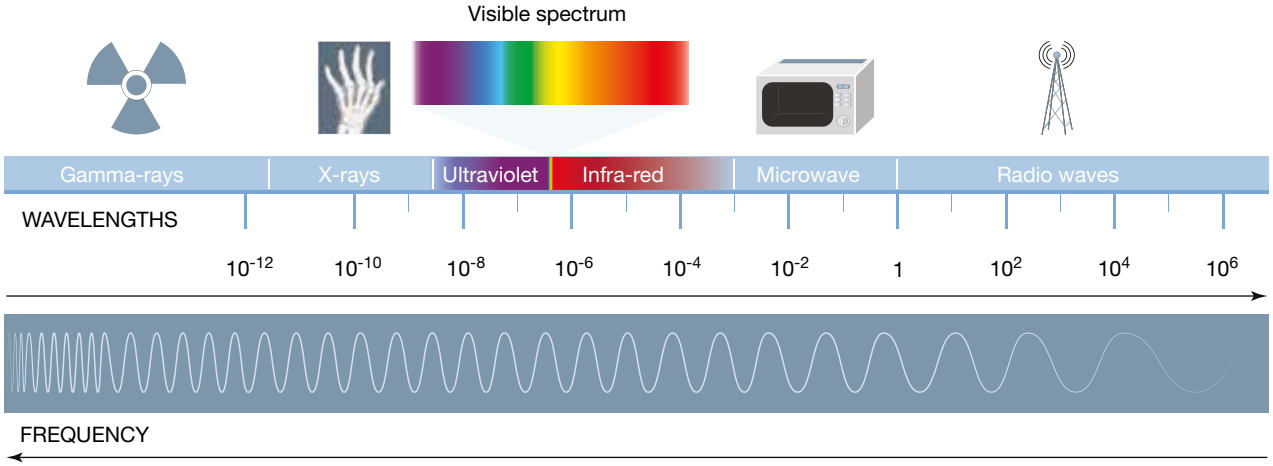

FIGURE 6.21 The electromagnetic spectrum.

6.6.2 Eyes in orbit

More than 2500 satellites are currently orbiting the Earth, many of them constantly watching the Earth's surface and atmosphere. Others provide views of the universe that could never be seen from the Earth's surface.

Trash 'n' treasure in orbit

Some of the satellites orbiting the Earth are active and use radio signals to send streams of data down to the surface. Others have stopped working but continue to circle the globe. Some satellites in lower orbits will gradually slow down as a result of the thin atmosphere. They will spiral in towards the Earth in a fiery finish as they burn up on re-entry. The fate of others far beyond the atmosphere is an eternity of circling the Earth. They have joined the pile of 'space junk' gradually accumulating in near-Earth orbit.

All satellites orbiting the Earth are held there by the Earth's gravitational pull directed to the planet's centre. This means that the centre of every orbit coincides with the centre of the Earth. Some orbits skim as close as a few hundred kilometres above the surface. Others take a more distant view. The time taken for one complete revolution (the period of orbit) of a satellite depends on its height above the Earth. Greater heights result in greater periods.

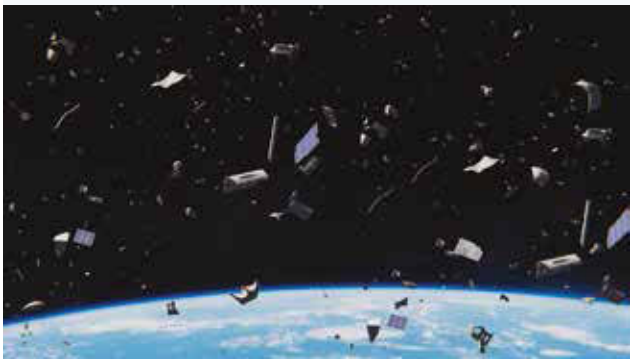

FIGURE 6.22 Space debris orbiting in Earth's orbit

Looking in, looking out

Artificial satellites can be used to look at the Earth or to look into space. An inward-looking satellite can sweep the surface of the Earth every day, using cameras and remote sensors to observe and measure events on the surface hundreds or thousands of kilometres below. An outward-looking satellite can see directly into space, its view unobstructed by the atmosphere, pollution or dust. Light pollution, an increasing problem for Earth-bound observers as our cities grow, is not an issue for an observer in space.

Inward-looking satellites are used for:

- collecting weather and climate data, providing early warning of events (such as volcanic activity and changing ocean currents) and showing long-term trends
- collecting data used for mineral exploration, crop analysis, mapping, and identifying long-term erosion or degradation
- strategic defence ('spy-in-the-sky') systems
- communications for telephones, television, radio and computer data.

Outward-looking satellites are used for:

- observing the other planets and bodies circling the Sun
- observing stars, galaxies and other remote objects in space
- watching for comets and asteroids that may hit the Earth
- listening for signs of extraterrestrial life.

on Resources

Video eLessons The biggest radio telescope in the world (eles-2726)
The 'Very Large Array' satellite dishes at Twilight in New Mexico, USA (eles-2727)

The International Space Station

The International Space Station (ISS) was completed in 2011 with the support of a number of different space agencies. The primary purpose of the ISS was to provide laboratories in space for research into microgravity and fields such as medicine, geology and technology. The ISS also provides the opportunity to investigate the effect of a space environment on humans and prepare for the exploration of Mars and beyond by humans.

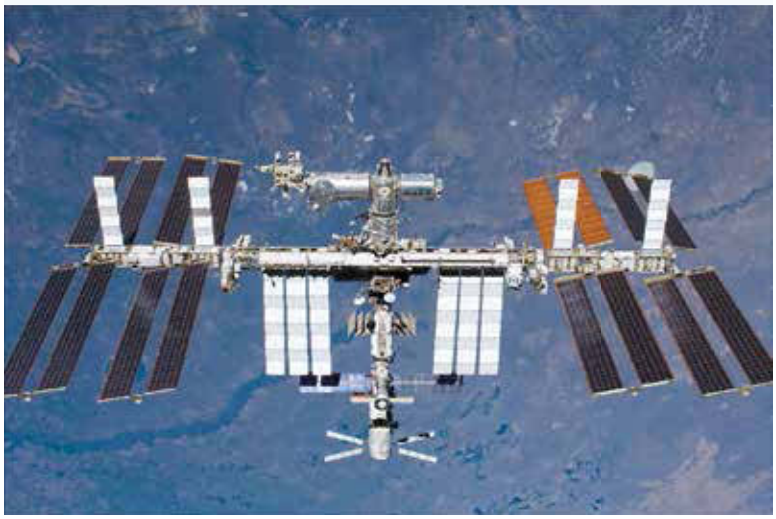

FIGURE 6.23 The International Space Station in orbit

The ISS is able to provide similar images to those from other inward-looking satellites, but also has the advantage of having a crew who can respond to unfolding events immediately, rather than waiting for further 'instructions' from the ground. This is especially helpful when natural disasters such as volcanic eruptions, earthquakes and tsunamis occur. In addition, the orbit of the ISS is different from most other satellites and is able to collect images at different and often more suitable times. The ISS orbits the Earth once every 90 seconds and the crew can direct cameras to anywhere on Earth, making it extremely versatile.

on Resources

Weblinks Spot the ISS depending on your location
Live Space Station tracking map

Hubble Space Telescope

The Hubble Space Telescope is an example of an outward-looking satellite. It was carried into orbit about 600 kilometres above the Earth's surface by the space shuttle *Discovery* in 1990. The Hubble Space Telescope (see figure 6.24) collects images by collecting and analysing data in the form of visible light, **ultraviolet radiation** and **infra-red radiation** from deep space. It produces spectacularly clear images that are relayed back to Earth by radio waves.

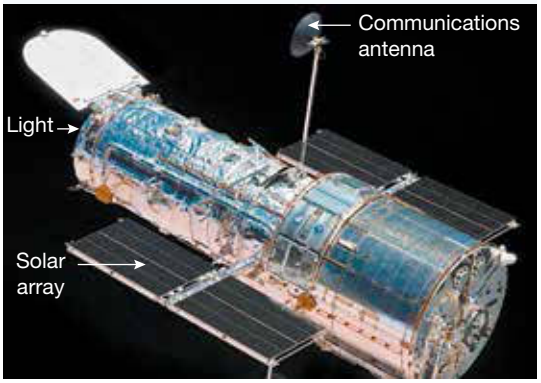

FIGURE 6.24 The Hubble Space Telescope is the only telescope designed to be serviced and improved in space by astronauts.

The Hubble Space Telescope was the first space telescope that could be serviced while in orbit, and its useful life has been dependent on transporting astronauts to and from Earth aboard space shuttles. NASA's space shuttle program has now ceased, so servicing is no longer possible. When the orbiting telescope stops functioning it will be 'deorbited' by an unmanned space mission so that it plunges harmlessly into the ocean. However, the recent success of the privately owned Space X mission taking astronauts to the ISS means these plans for the Hubble Space Telescope may change.

The Hubble Space Telescope will eventually be replaced by the James Webb Space Telescope, which will collect infra-red radiation from the most distant parts of the universe. At the time this book was published, the launch has been rescheduled to March 2021 due to uncertainty in government funding.

Several other space telescopes are in orbit around the Earth that collect radiation from parts of the electromagnetic spectrum. They include the Chandra X-ray Observatory, carried into orbit by the space shuttle *Columbia* in 1999. Most **X-rays** coming from neutron stars and black holes approaching the Earth are absorbed by the atmosphere. The Chandra is able to gather data that could never be collected by X-ray telescopes on Earth's surface.

ultraviolet radiation invisible radiation similar to light but with a slightly higher frequency and more energy

infra-red radiation invisible radiation emitted by all warm objects

X-rays high energy electromagnetic waves that can be transmitted through solids and provide information about their structure

supercomputers computers with the fastest processing capacity available

Data overload?

The unprecedented amount of data coming from telescopes of all types on the ground and in orbit requires processing by **supercomputers** with capabilities well beyond those of personal computers and even large computers used in most industries. IT specialists play a crucial role in developing new and faster computer systems to ensure that exploration of the universe is not limited by data overload.

on Resources

Video eLessons The Hubble Space Telescope (eles-2725)
Expedition 34: International Space Station (eles-2728)

Interactivity Hubble Space Telescope (int-5867)

6.6.3 An accelerating expansion

In 1997, a group of astrophysicists, including Australian National University's Professor Brian Schmidt (see figure 6.25), presented evidence that the expansion of the universe was speeding up. Their research took several years to complete and required the analysis of images of the most distant supernovas that could be observed. The images were from light and infra-red telescopes in several locations, including Australia, and from the Hubble Space Telescope.

The successful outcome of the research was only possible with the use of advanced digital imaging sensors and powerful state-of-the-art computers. Brian Schmidt and two other members of the team of astrophysicists were awarded the Nobel Prize for Physics in 2011 for their research.

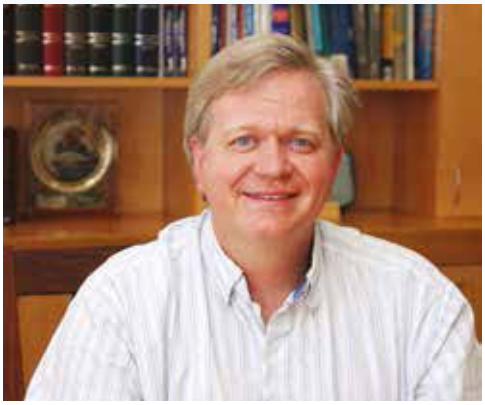

FIGURE 6.25 Professor Brian Paul Schmidt at ANU won the Nobel Prize for Physics in 2011.

ACTIVITIES: Research on the Centre for Astrophysics and Supercomputing

Find out about the research conducted by the Centre for Astrophysics and Supercomputing in Melbourne. Report on:

a. the areas of research being conducted
b. the range of courses available for students with an interest in the universe
c. career opportunities in astrophysics and supercomputing.

Australia has always played a crucial role in space missions and space exploration. Use the internet to research and report on the role of each of the following Australian facilities in space exploration and the way in which they are funded.

a. Australia Telescope Compact Array
b. Canberra Deep Space Communication Complex
c. Parkes radio telescope

Identify one scientist, engineer or IT specialist who works at one of the facilities listed and write a brief report about his or her role in investigating the universe.

6.6.4 Telescope of the future

The Square Kilometre Array (SKA) is a new radio telescope currently being designed with the cooperation of seven countries including Australia, the United Kingdom, South Africa (figure 6.26) and China.

The SKA will consist of thousands of dish-shaped antennas in South Africa and Australia, linked together by optical fibre. It will be about 50 times as sensitive as the best of the current generation of radio telescopes and will be able to scan the sky up to 10 000 times faster. The SKA is scheduled to be in full operation in 2027. It will allow astronomers to investigate events that took place within the first second after the Big Bang and fill gaps in our knowledge of the period when the universe became dark and the first galaxies formed.

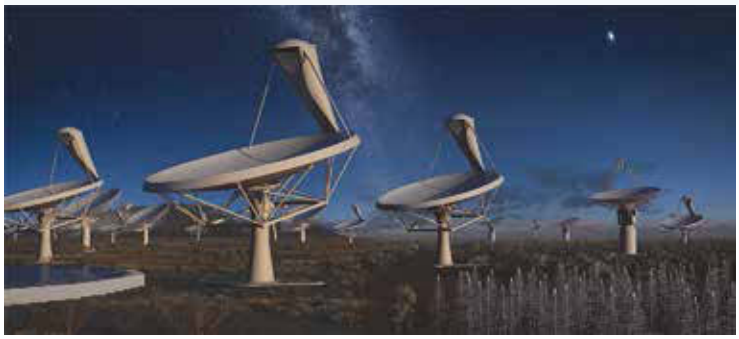

FIGURE 6.26 An artist's impression of the dishes that will be installed in the Karoo desert in South Africa

The SKA is sensitive enough to detect weak extraterrestrial signals (if they exist) and planets in other galaxies capable of supporting life. The SKA should also provide answers to questions about distant galaxies, **dark energy**, gravity and magnetism.

dark energy a theoretical form of energy that may exist throughout the universe

Resources

eWorkbook Telescopes (ewbk-6637)

assessON Additional automatically marked question sets

6.6 Exercise

learnON

To answer questions online and to receive **immediate feedback** and **sample responses** for every question, go to your learnON title at www.jacplus.com.au.

Select your pathway

LEVEL 1	LEVEL 2	LEVEL 3
Questions	Questions	Questions
1, 3, 4	2, 6, 7	5, 8, 9

Remember and understand

1. MC What are two advantages of Earth-based radio telescopes over light telescopes?
   A. They are able to detect radio waves through daylight hours.
   B. Images produced by single radio telescopes are extremely sharp.
   C. They observe visible light to produce images.
   D. They are able to detect radio waves through cloud and atmosphere.
2. Complete the following description of single radio telescopes.
   Images produced by single radio telescopes are not very _____ . To solve this problem, signals from groups of telescopes pointed at the _____ are combined to produce _____ images.
3. Outline the advantages of space telescopes over telescopes on the Earth's surface.
4. MC What information can be revealed by images from radio telescopes?
   A. Size
   B. Position
   C. Composition of stars
   D. All of the above

Apply and analyse

5. Which part or parts of the electromagnetic spectrum have been collected by the Hubble Space Telescope?
6. MC Select two reasons the International Space Station is useful as an inward-looking satellite.
   A. It has a crew who can respond to unfolding events immediately, unlike other satellites which must receive new programming from the ground.
   B. The images it produces are sharper than any other telescope in the world.
   C. Its primary purpose is to provide laboratories in space for research into microgravity and fields such as medicine, geology and technology.
   D. It is able to collect images at different and often more suitable times.

Evaluate and create

7. Explain why fast computers are important to exploration of the universe.
8. Explain why orbiting space telescopes have a limited lifetime.
9. SIS Outline at least four reasons there can be uncertainty about the launch dates of future space missions and projects like the Square Kilometre Array.

Fully worked solutions and sample responses are available in your digital formats.

6.7 Thinking tools — Matrixes

6.7.1 Tell me

What is a matrix?

A matrix is a very useful thinking tool that can assist you in identifying similarities and differences between topics. They are sometimes called tables, grids or decision charts.

Why use a matrix?

A matrix helps to identify common points between topics. If you have multiple topics of which you need to compare features, a matrix is an incredibly helpful way to do this.

FIGURE 6.27 An example matrix or decision chart

Topic	Feature A	Feature B	Feature C	Feature D
1	✓		✓	✓
2		✓		
3		✓		✓

6.7.2 Show me

To create a matrix:

1. Write the topics being compared in the left column of the matrix (the example shown in figure 6.28 lists different stars).
2. Write the characteristics to be compared along the top row of the matrix.
3. If a characteristic applies to a topic, put a tick in the appropriate cell of the matrix. The matrix now shows how the various topics are related.

FIGURE 6.28 A matrix comparing different stars

	Type of star	Forms from small stars	Positive absolute magnitude
Red giant	✓	✓	
White dwarf	✓	✓	✓
Supergiants	✓		

6.7.3 Let me do it

6.7 ACTIVITIES

1. Copy and complete the following matrix around the Big Bang and Steady State theories.

Statement	Big Bang theory	Steady State theory
a. The universe has no beginning.		✓
b. The universe began with a single point called singularity.		
c. The universe is expanding.		
d. The universe always looks the same.		
e. The red shift in the spectrum of visible light coming from stars and galaxies provides evidence for the theory.		
f. New stars and galaxies are created to replace those that move away due to expansion of the universe.		
f. This theory explains the amount of the helium in the universe.		
h. This theory is supported by the measurement of the current temperature of the universe (about – 270 °C)		

2. Use matrixes to compare the following.

a. Radio telescopes and light telescopes
b. Inward-looking satellites and outward-looking satellites
c. Red giants and white dwarfs
d. Living in space and living on Earth

Fully worked solutions and sample responses are available in your digital formats.

6.8 Review

Access your topic review eWorkbooks

Topic review Level 1	Topic review Level 2	Topic review Level 3
ewbk-4596	ewbk-4598	ewbk-4600

on Resources

6.8.1 Summary

Observing the night sky

- The stars in the sky rotate in position, but remain in fixed patterns or constellations.
- Groups of stars are known as galaxies.
- Clusters of galaxies, clouds of gas and dust are referred to as nebulae.

Stars — A life story

- Denser sections of dust and gas eventually reach such a high density that gravity takes hold and a nebula cloud forms.
- It is this denser cloud that eventually forms into stars.
- The brightness on a star depends on its actual brightness (its magnitude) and its distance from Earth.
- The relationship between absolute magnitude and temperature is observed in the Hertzspurg–Russell diagram.
- The colour of a star depends on its temperature.
- Smaller stars eventually expand and become red giants. Eventually these become planetary nebulae as outer layers are thrown off. The star that remains fades into a white dwarf and eventually dies and disappears.
- Larger stars come to a more violet end and form into supergiants. These blow up in explosions known as supernovas, which may form into neutron stars or black holes.

The changing universe

- The spectra of stars can be in certain frequencies. Stars that are moving away from Earth shift towards lower, 'redder', frequencies known as redshift. Stars moving closer to the Earth experience blueshift.
- Due to the redshift effect, we can infer that most objects in the universe are moving away from us, becoming more red in appearance.

How it all began

- The two major theories on the formation of the universe are the Big Bang theory and the Steady State theory.
- The Big Bang theory suggests that no space or time existed at the beginning of time. All that existed was energy, concentrated into a singularity. The universe formed and expanded from this singularity.

Eyes on the universe

- Light telescopes have been used to observe what lies beyond. As technology becomes more powerful, we can see more and more of the universe, including through the use of radio telescopes, which can detect tiny amounts of energy.
- Satellites constantly orbit the Earth — some provide us information about the Earth, while others provide views of the universe.

6.8.2 Key terms

absolute magnitude actual brightness of a star

absolute zero temperature at which the particles that make up an object or substance have no kinetic energy, approximately –273.15 °C

apparent magnitude brightness of a star as seen from Earth

Big Bang theory a theory which states that the universe began about 15 billion years ago with the explosive expansion of a singularity

Big Chill theory a theory which proposes that the expansion of the universe will continue indefinitely until stars use up their fuel and burn out

Big Crunch theory a theory which proposes that the universe will snap back on itself resulting in another singularity

Big Rip theory a theory which proposes that the universe will rip itself apart due to accelerating expansion

black hole the remains of a star, which forms when the force of gravity of a large neutron star is so great that not even light can escape

blueshift shift of lines of a spectral pattern towards the blue end when a light source is moving rapidly towards the observer

constellations groups of stars that were given a particular name because of the shape the stars seem to form in the sky when viewed from Earth

cosmology the study of the beginning and end of the universe

dark energy a theoretical form of energy that may exist throughout the universe

ecliptic the path that the sun traces in the sky during the year

electromagnetic radiation waves produced by the acceleration of an electric charge and that have an electric field and a magnetic field at right angles to each other

galaxies very large groups of stars and dust held together by gravity

infra-red radiation invisible radiation emitted by all warm objects

light-year the distance travelled by light in one year

main sequence area on the Hertzsprung–Russell where the majority of stars are plotted that produce energy by fusing hydrogen to form helium

Milky Way galaxy that includes our Sun as well as 200–400 billion other stars

nebulae clouds of dust and gas that may be pulled together by gravity and heat up to form a star

neutron star extremely dense remnants of a supernova in which protons and electrons in atoms are fused to form neutrons

nuclear fusion joining together of the nuclei of lighter elements to form another element, with the release of energy

nuclear reactions reactions involving the breaking of bonds between the particles (protons and neutrons) inside the nuclei of atoms

parallax apparent movement of close stars against the background of distant stars when viewed from different positions around the Earth's orbit

planet large object that orbits a star and does not produce its own light

planetary nebula ring of expanding gas caused by the outer layers of a star less than eight times the mass of our sun being thrown off into space

positrons positively charged electrons

protostar the final stage of development of a star in which the temperature is not quite high enough for nuclear fusion to occur

pulsars a spinning neutron star that can be detected using radio telescopes

pulsating star star that periodically expands due to an increase in core temperature and then cools and contracts under gravity

quasars one of many extremely distant, very massive sources of high-energy radio-frequency electromagnetic radiation, of unknown structure

radio telescope a telescope that can detect radio waves from distant objects

red giant star in the late stage of its life in which helium in its core is fused to form carbon and other heavier elements

redshift shift of lines of a spectral pattern towards the red end when the source is moving away from the observer

scientific notation a way of writing very large or small numbers, using power notation; e.g. 1.5×10^8 km

singularity a single point of immense energy present at the time of the Big Bang

spectrum light from a source separated out into the sequence of colours, showing the different frequencies

Steady State theory a theory which states that there was no beginning to the universe and that the universe does not change in appearance

supercomputers computers with the fastest processing capacity available

supergiant very large star that is expanding while running out of fuel, and will eventually explode

supernova huge explosion that happens at the end of the life cycle of supergiant stars

ultraviolet radiation invisible radiation similar to light but with a slightly higher frequency and more energy

wavelengths invisible radiation similar to light but with a slightly higher frequency and more energy

white dwarf the core remaining after a red giant has shed layers of gases

X-rays high energy electromagnetic waves that can be transmitted through solids and provide information about their structure

Resources

Digital document	Key terms glossary (doc-34907)
eWorkbooks	Study checklist (ewbk-4602) Literacy builder (ewbk-4603) Crossword (ewbk-4605) Word search (ewbk-4607)
Practical investigation eLogbook	Topic 6 Practical investigation eLogbook (elog-0470)

6.8 Exercise

learnON

To answer questions online and to receive **immediate feedback** and **sample responses** for every question, go to your learnON title at www.jacplus.com.au.

Select your pathway

LEVEL 1	LEVEL 2	LEVEL 3
Questions 1, 4, 5, 9, 13	Questions 3, 6, 7, 11, 12	Questions 2, 8, 10, 14

Remember and understand

1. MC During which process is energy emitted by stars?
   - A. Gas and dust collapsing and forming a cloud (nebulae)
   - B. Nuclear fission
   - C. Extinction
   - D. Nuclear fusion
2. MC Explain the difference between the apparent magnitude of a star and its absolute magnitude.
   - A. The apparent magnitude is a measure of how bright a star appears to be from the Earth, while the absolute magnitude is a measure of how far away from Earth a star is.
   - B. The absolute magnitude is a measure of how bright a star appears to be from the Earth, while the apparent magnitude is a measure of how far away from Earth a star is.
   - C. The apparent magnitude is a measure of how bright a star appears to be from the Earth, while the absolute magnitude is a measure of how much light a star emits.
   - D. The absolute magnitude is a measure of how bright a star appears to be from the Earth, while the apparent magnitude is a measure of how much light a star emits.
3. MC What makes stars group together to form galaxies?
   - A. Gravitational attraction
   - B. Nuclear fission
   - C. Absolute magnitude
   - D. The ecliptic
4. What do the black lines in the spectra of light emitted by a star tell us?
5. For what do each of the following abbreviations stand?
   - a. COBE
   - b. WMAP
   - c. ISS
6. Complete the following paragraph to explain the difference between a neutron star and a black hole.
   A _____ is formed from the dense remains of a _____. It has a solid core of _____, which is formed when gravity forces the protons and electrons together. If this neutron core is sufficiently large (about three times the mass of our Sun), the gravitational forces are so great that everything is 'sucked in' — even light. Such a core becomes a _____.

Apply and analyse

7. SIS Use the data in the provided table to answer the following questions.

TABLE Apparent and absolute magnitudes of stars and constellations

Star and constellation	Apparent magnitude	Absolute magnitude
Sun	–27	+4.7
Sirius (Canis Major)	–1.5	+8.7
Canopus (Carina)	–0.73	–4.6
Alpha Centauri (Centaurus)	–0.33	+4.7
Rigel (Orion)	+0.11	–7.5
Beta Centauri (Centaurus)	+0.60	–5.0
Betelgeuse (Orion)	+0.80	–5.0
Aldebaran (Taurus)	+0.85	–0.3
Alpha Crucis (Southern Cross)	+0.90	–3.9

Which of the stars Alpha Centauri, Betelguese and Rigel:
   a. is brightest when viewed from Earth on a clear night?
   b. has the greatest actual brightness?
   c. is faintest when viewed from the Earth on a clear night?
8. SIS How have scientists gained their knowledge of the life and death of stars if the processes involved take millions of years to occur?
9. SIS Two different theories about the beginning of the universe emerged during the twentieth century.
   a. Name the two theories.
   b. Describe which theory proposed that there was no beginning.
   c. Explain which theory lost favour in 1965. Why did it lose favour?
10. Explain what cosmic microwave background radiation is and why it exists.

Evaluate and create

11. Explain the difference between a ground and a space telescope, and provide one example for each.
12. SIS Outline two major advantages of using radio telescopes instead of light telescopes to view events in deep space from the Earth's surface.
13. Explain the purpose of the International Space Station.
14. Explain why Brian Schmidt was awarded the Nobel Prize for Physics in 2011.

Fully worked solutions and sample responses are available in your digital formats.

on Resources

eWorkbook Reflection (ewbk-3038)

teachon

Test maker
Create customised assessments from our extensive range of questions, including teacher-quarantined questions.
Access the assignments section in learnON to begin creating and assigning assessments to students.

RESOURCE SUMMARY

on Resources

Below is a full list of **rich resources** available online for this topic. These resources are designed to bring ideas to life, to promote deep and lasting learning and to support the different learning needs of each individual.

6.1 Overview

eWorkbooks
- Topic 6 eWorkbook (ewbk-4580)
- Student learning matrix (ewbk-4584)
- Starter activity (ewbk-4582)

Video eLesson
- Hubble and the expansion of the universe (eles-1766)

Practical investigation eLogbook
- Topic 6 Practical investigation eLogbook (elog-0470)

6.2 Observing the night sky

eWorkbook
- Observing stars (ewbk-4585)

Video eLessons
- Twinkle, twinkle (eles-0071)
- Star trails (eles-2724)

Practical investigation eLogbook
- Investigation 6.1: The effect of parallax (elog-0472)

Weblink
- Star maps

6.3 Stars — A life story

eWorkbooks
- The brightness of stars (ewbk-4587)
- Star life cycles (ewbk-4588)

Video eLessons
- Biggest bang (eles-1074)
- Supernova (eles-2032)

Interactivity
- Star cycle (int-0679)

Practical investigation eLogbooks
- Investigation 6.2: Heat produced by compressing a gas (elog-0473)
- Investigation 6.3: Seeing the colour of stars (elog-0474)

6.4 The changing universe

eWorkbook
- The expanding universe (ewbk-4591)

Video eLesson
- The expanding universe (eles-0038)

Interactivities
- Shifting spectral lines (int-0678)
- Expansion of the universe (int-0057)

Practical investigation eLogbook
- Investigation 6.4: Redshift of light (elog-0478)

6.5 How it all began

eWorkbook
- The Big Bang (ewbk-4592)

Video eLesson
- Entropy: Is the end of the universe nearer than we thought? (eles-1073)

Weblink
- How will the universe end, and could anything survive?

6.6 Eyes on the universe

eWorkbook
- Telescopes (ewbk-6637)

Video eLessons
- The biggest radio telescope in the world (eles-2726)
- The 'Very Large Array' satellite dishes at Twilight in New Mexico, USA (eles-2727)
- The Hubble Space Telescope (eles-2725)
- Expedition 34: International Space Station (eles-2728)

Interactivity
- Hubble Space Telescope (int-5867)

Weblinks
- Spot the ISS depending on your location
- Live Space Station tracking map

6.8 Review

Digital document
- Key terms glossary (doc-34907)

eWorkbooks
- Topic review Level 1 (ewbk-4596)
- Topic review Level 2 (ewbk-4598)
- Topic review Level 3 (ewbk-4600)
- Literacy builder (ewbk-4603)
- Crossword (ewbk-4605)
- Word search (ewbk-4607)
- Reflection (ewbk-3038)

Practical investigation eLogbook
- Topic 6 Practical investigation eLogbook (elog-0470)

To access these online resources, log on to **www.jacplus.com.au**.

7 Global systems

LEARNING SEQUENCE

7.1 Overview 452
7.2 Global systems 454
7.3 Climate patterns 468
7.4 Climate change 475
7.5 Biodiversity and climate change 488
7.6 Cool solutions 498
7.7 Thinking tools — Fishbone diagrams 509
7.8 Project — Fifty years later 511
7.9 Review 512

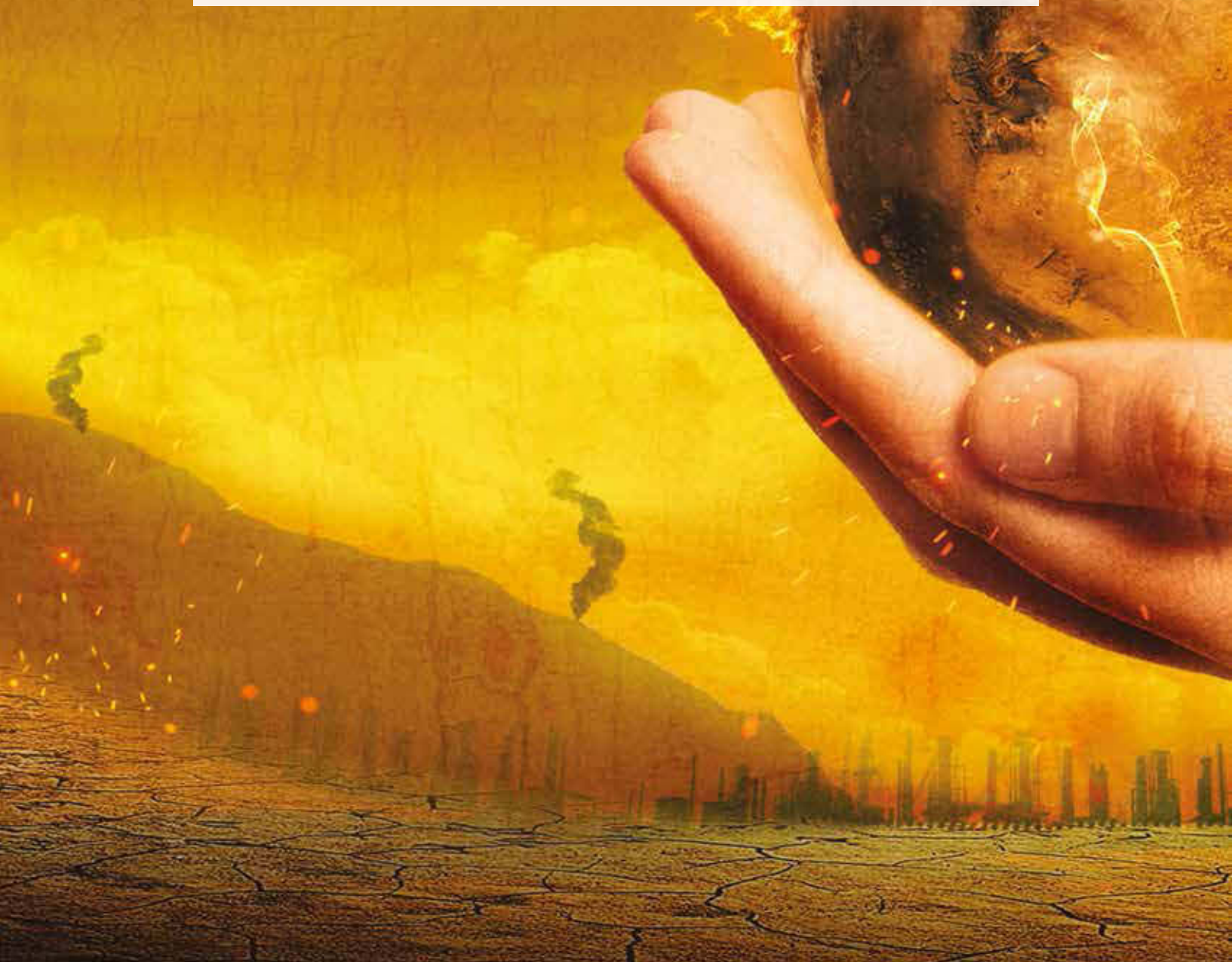

7.1 Overview

Numerous **videos** and **interactivities** are embedded just where you need them, at the point of learning, in your learnON title at www.jacplus.com.au. They will help you to learn the content and concepts covered in this topic.

7.1.1 Introduction

We are living in the anthropocene era — an age in which humans are dominating and disrupting many of our planet's natural systems. Advances in technology have increased our knowledge and understanding of life on our planet. These advances have also enabled the development and production of objects designed to make our lives easier. Increasing demand for the latest fashion, mobile phones, appliances, toys and plastic packaging, however, comes at a cost to our planet. In a time where climates are changing and we are beginning to understand how this will affect our future, we all now need to push for change. How can we apply our scientific understanding to care for our planet and those we share it with? If we don't do anything, what will this Earth look like in 100 years?

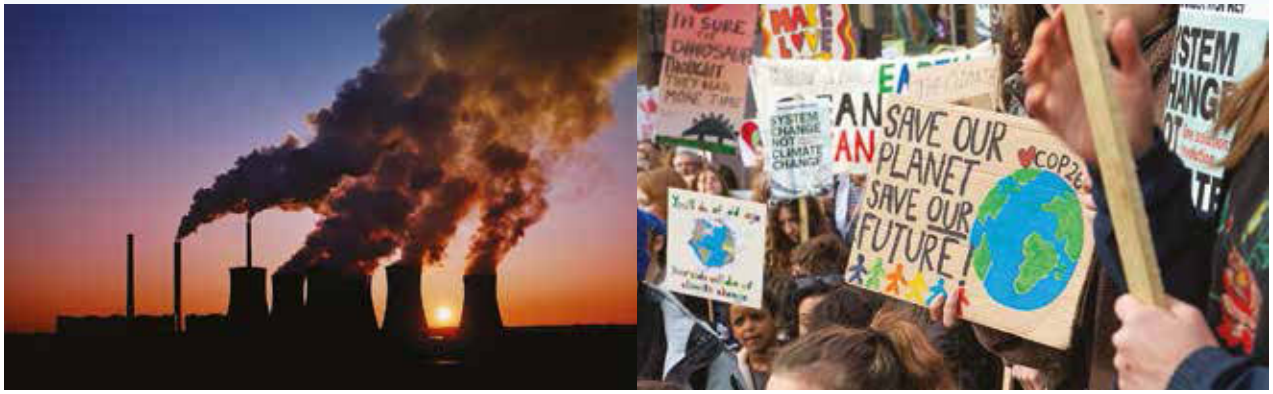

FIGURE 7.1 A coal-powered plant and student activists protesting in 2020

on Resources

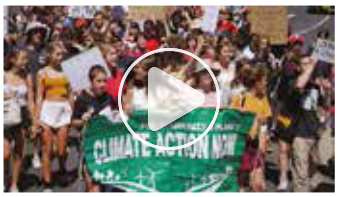

Video eLesson Climate change protests (eles-4175)

Watch this video to observe part of the Strike for Climate rally in 2019, as more individuals push for change in order to protect the environment.

7.1.2 Think about global systems

1. Which species is being blamed for causing the sixth mass extinction?
2. What has both a 'layer' and a 'zone' in it?
3. When is the 'laughing gas' nitrous oxide nothing to laugh about?
4. If global cooling did increase the size of the human brain, what effects might global warming have?
5. Are humans still evolving?
6. Are you a climate-change sceptic?

7.1.3 Science inquiry

Are you involved in causing the sixth mass extinction?

Many scientists suggest that humans have unleashed the sixth mass extinction in Earth's history. Human activities such as destroying habitats, overhunting, overfishing, introducing species, spreading diseases and burning fossil fuels are thought to be the key triggers of this mass destruction.

Five other mass extinctions have been recorded over the past 540 million years. Fossil evidence suggests that in each of these other mass extinctions, at least 75 per cent of all animal species were destroyed. These extinctions are thought to have been caused by climate changes.

Scientists suggest that, prior to human expansion about 500 years ago, mammal extinctions were very rare. On average, only two species died out every million years. In the last 500 years, however, at least 80 of 5570 mammal species have become extinct. This is alarming in terms of **biodiversity**.

Of concern is the increasing list of critically endangered or currently threatened species. If these species become extinct and biodiversity loss continues, scientists suggest that the sixth mass extinction could arrive within 3 to 22 centuries. While this may seem like a long time frame, compared with all but one of the other five mass extinctions it is considered by palaeobiologists to be fast.

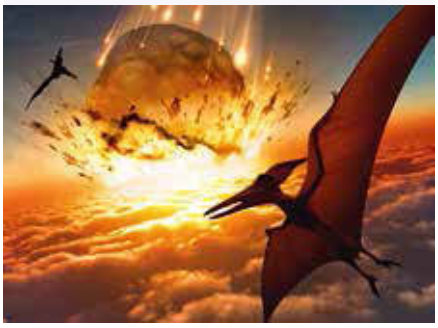

FIGURE 7.2 An asteroid, leading to dust clouds, firestorms and global cooling, is thought to have led to the most abrupt mass extinction event. This event occurred around 65 million years ago, and wiped out an estimated 76 per cent of species (including dinosaurs).

Questioning and predicting

1. a. Compare the rate of mammal extinction prior to and after human expansion.
   b. Suggest what effect this extinction rate has on biodiversity.
   c. Suggest why scientists are concerned about loss of biodiversity.

Planning and conducting

2. Describe fieldwork that a scientist may consider to determine how human expansion affected extinction rates of other organisms. and how this affects species numbers. Outline how a scientist may collect data, and how they would present it.

Analysing and evaluating

3. a. List examples of human activities suggested to be key triggers for the sixth mass extinction.
   b. Do you agree or disagree with the suggestion that humans are causing a mass extinction? Justify your response.

Communicating

4. a. Research and construct summary reports on the five recorded mass extinctions.
   b. Select one of the mass extinctions and write a story that could be acted out by characters living during the time of the extinction. Be sure to include examples of biodiversity prior to the mass extinction and then the biodiversity loss during or at the end of the extinction.
   c. Communicate your story to others using multimedia (for example, animation, slowmation or documentary), cartoons or songs.

biodiversity total variety of living things on Earth

on Resources

eWorkbooks	Topic 7 eWorkbook (ewbk-4828) Starter activity (ewbk-4830) Student learning matrix (ewbk-4832)
Video eLesson	Asteroid impact (eles-2730)
Practical investigation eLogbook	Topic 7 Practical investigation eLogbook (elog-0566)
learnon	Access and answer an online Pre-test and receive **immediate corrective feedback** and **fully worked solutions** for all questions.

7.2 Global systems

LEARNING INTENTION

At the end of this subtopic you will be able to describe how the biosphere supports all life on Earth, the importance of the various Earth cycles and how humans are impacting on these cycles.

7.2.1 The biosphere

All habitats on Earth are located in what could be considered a life-support zone known as the **biosphere**. This thin layer of our planet includes the atmosphere, the ocean depths, the upper part of Earth's crust and its sediments, and all living things (organisms).

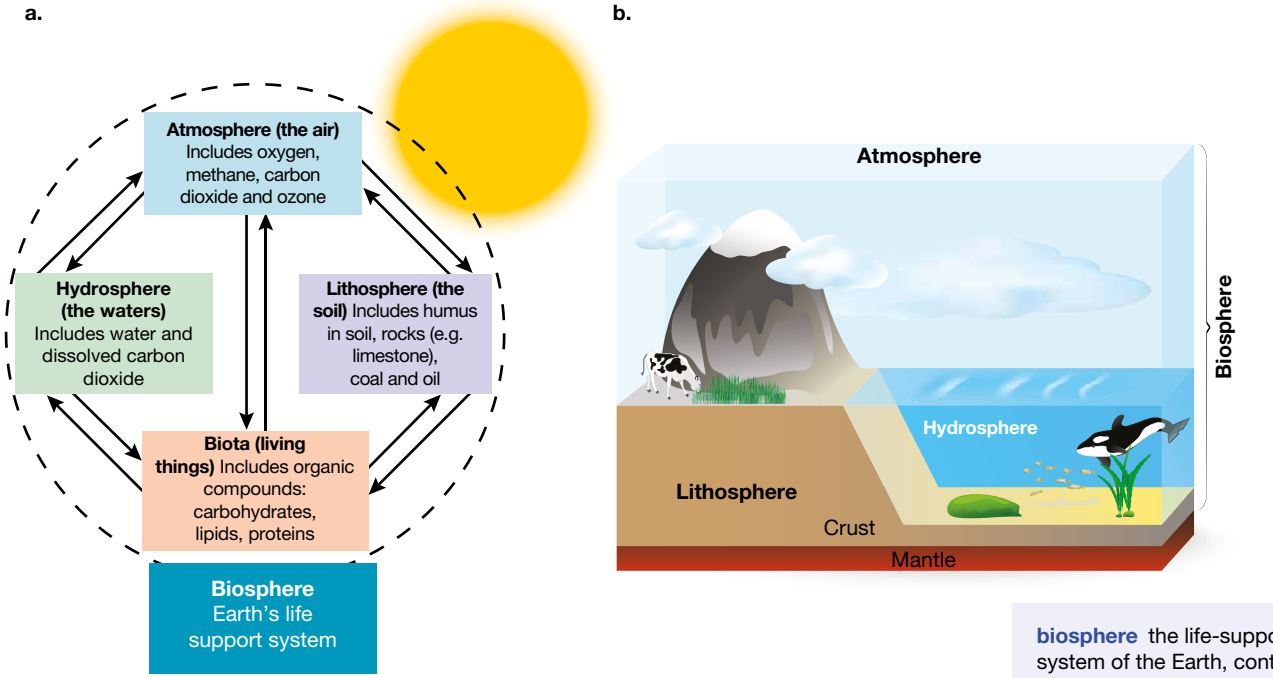

FIGURE 7.3 **a.** How the different spheres interact **b.** The components of the biosphere

The biosphere is the life-support system of our planet. It consists of the:

- **atmosphere**
- **lithosphere**
- **hydrosphere**
- **biota**.

Interactions occur between them all, and the radiant energy of the Sun. The biosphere includes all of the ecosystems on Earth, along with the carbon, nitrogen and phosphorus cycles.

biosphere the life-support system of the Earth, containing the atmosphere, lithosphere, hydrosphere and biota

atmosphere the layer of gases around the Earth

lithosphere the outermost layer of the Earth; includes the crust and uppermost part of the mantle

hydrosphere Earth's water from the surface, underground and air

biota the living things within a region or geological period

The atmosphere

The Earth's atmosphere (as shown in figure 7.4) is divided into the:

- **troposphere** (lower atmosphere) — approximately 6 to 17 kilometres high (depending on how close you are to Earth's equator or poles).
- **stratosphere** (upper atmosphere) — approximately 35 to 40 kilometres thick and containing an area known as the **ozone layer**. While this layer allows visible and infrared radiation from the Sun through, it absorbs ultraviolet (UV) radiation. This reduces the amount of damaging UV radiation reaching Earth's surface. Excessive absorption of UV radiation leads to skin cancer in humans.

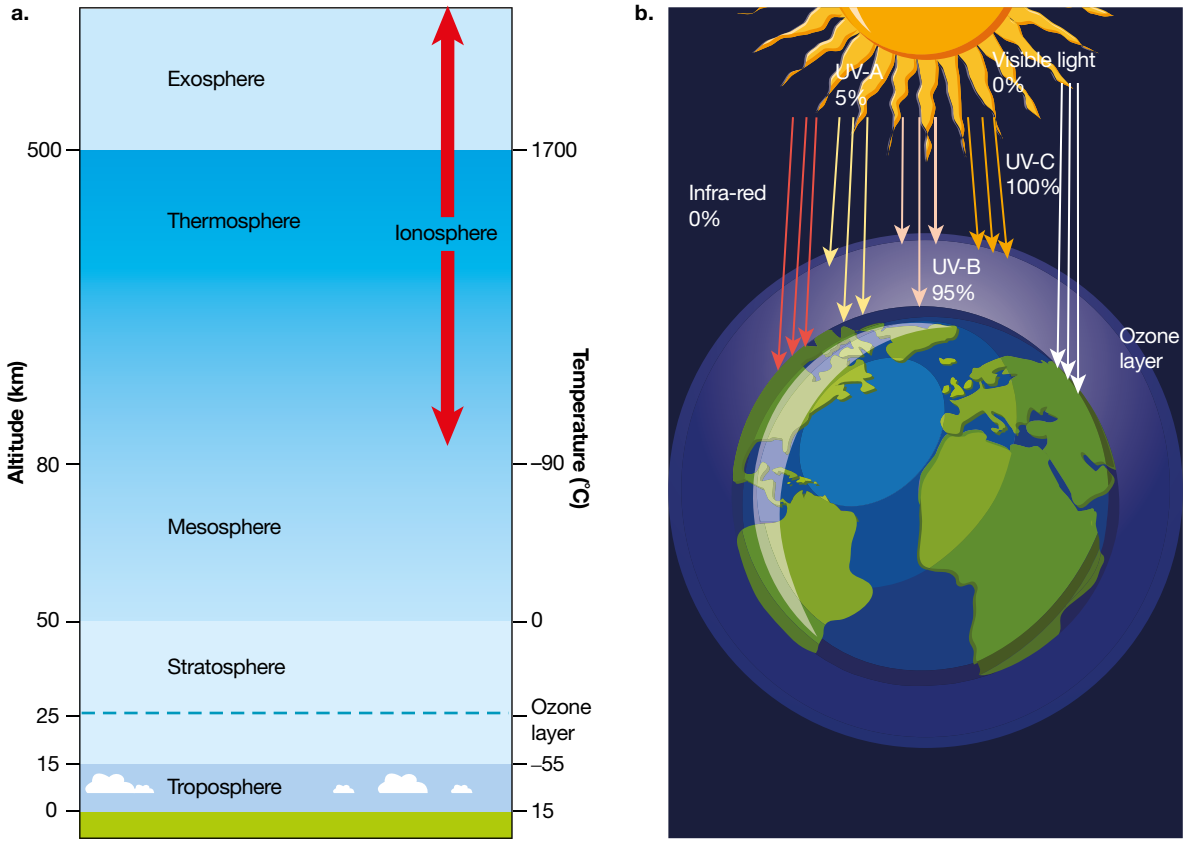

FIGURE 7.4 a. Layers in the Earth's atmosphere **b.** How the ozone layer in the stratosphere protects the Earth. The percentages show the amount of each type of radiation that is absorbed by the ozone layer.

The hydrosphere

The waters of our planet make up the hydrosphere and come from the surface of the planet, underground and from the air (approximately 4 per cent). The water cycle (seen in figure 7.5) demonstrates how water continually moves around in different states (ice, liquid and gas).

Why is water so important? All organisms on Earth require water to survive. For example, if plants do not have water, they will die and, consequently, consumers of these plants will also perish and so on. The evaporation of water from the sea surface is also important for the movement of heat as part of the climate system. This evaporation helps cool the surface of the ocean and helps to reduce the greenhouse effect.

troposphere the layer of the atmosphere closest to the Earth's surface, containing closely packed particles of air

stratosphere the second layer of the atmosphere up to about 55 km above the Earth's surface, between the troposphere and the mesosphere

ozone layer a layer in the stratosphere, about 25 km above Earth, that has high concentrations of ozone gas

int-8100
ewbk-4833
eles-0062

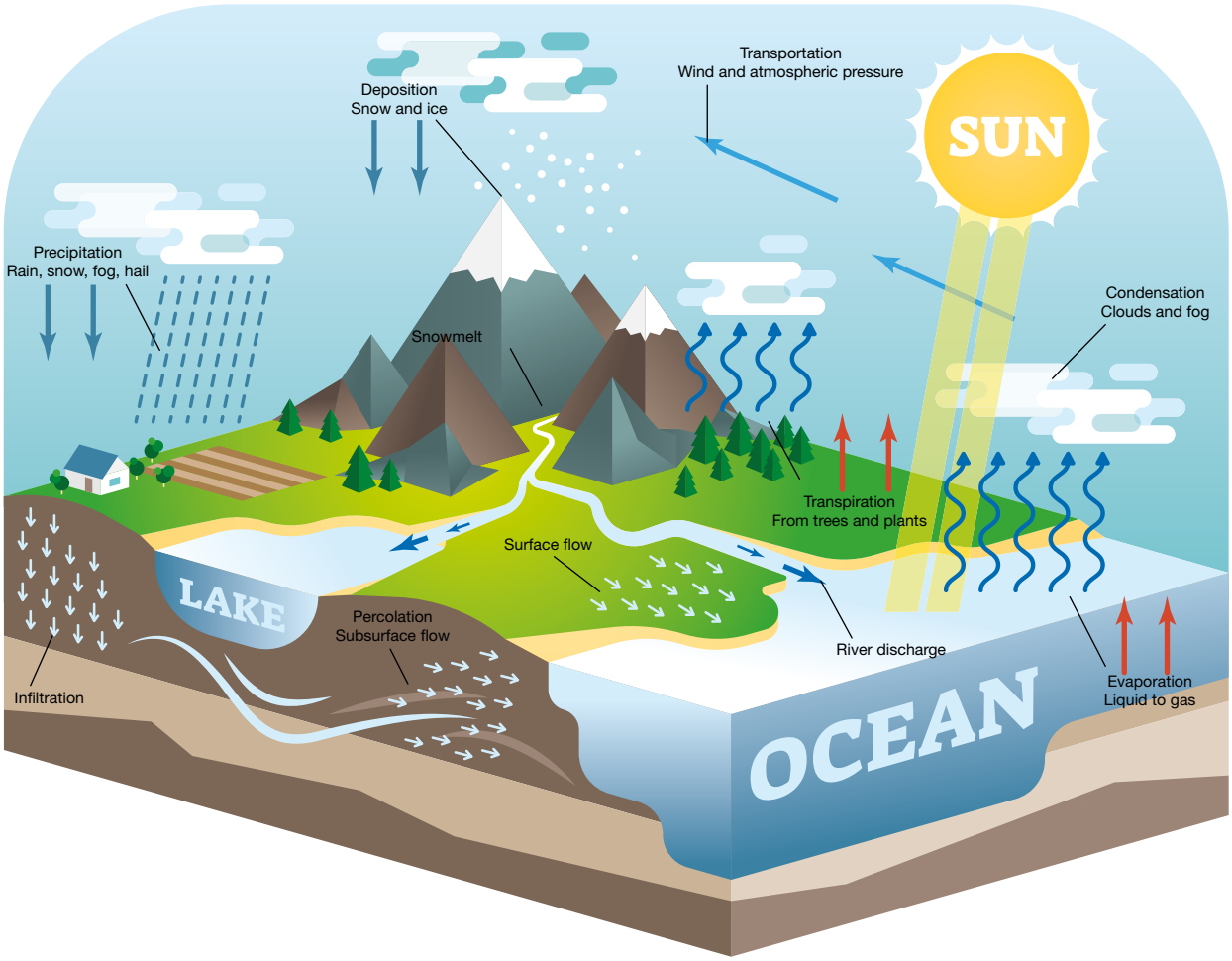

FIGURE 7.5 The water cycle and the continual movement of water in the hydrosphere

The lithosphere

Earth's rocky crust (consisting of igneous, sedimentary and metamorphic rocks) and soil make up the lithosphere.

The land surface of our planet is divided into regions called **biomes**. These are regions influenced by environmental factors (such as latitude, temperature and rainfall) that determine the type of vegetation that can survive in an area. These factors can be used to predict the type of biome that may exist there. Figures 7.6 and 7.7 show examples of Earth's biomes and the relationship between the distribution of vegetation types and temperature and rainfall.

biomes regions of the Earth divided according to dominant vegetation type

int-8228

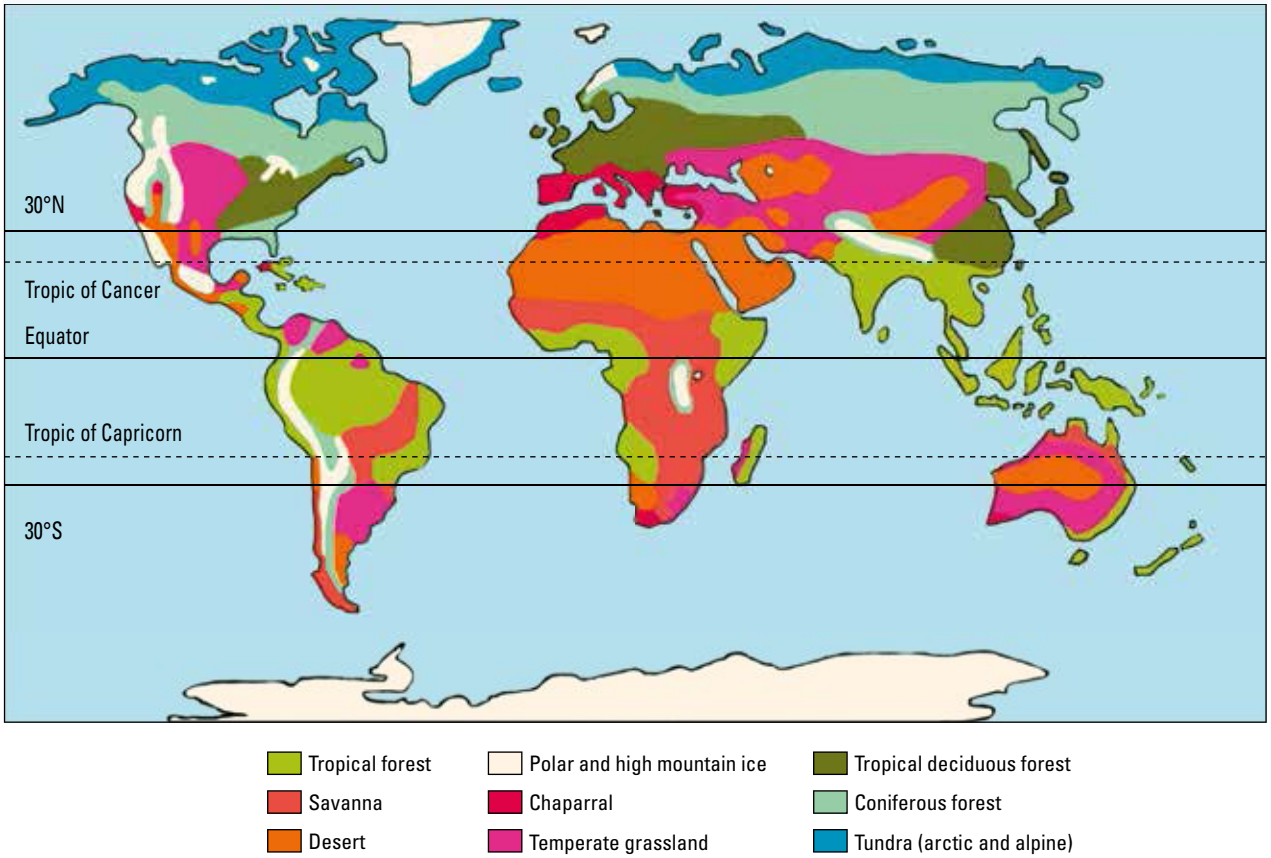

FIGURE 7.6 The different biomes on Earth

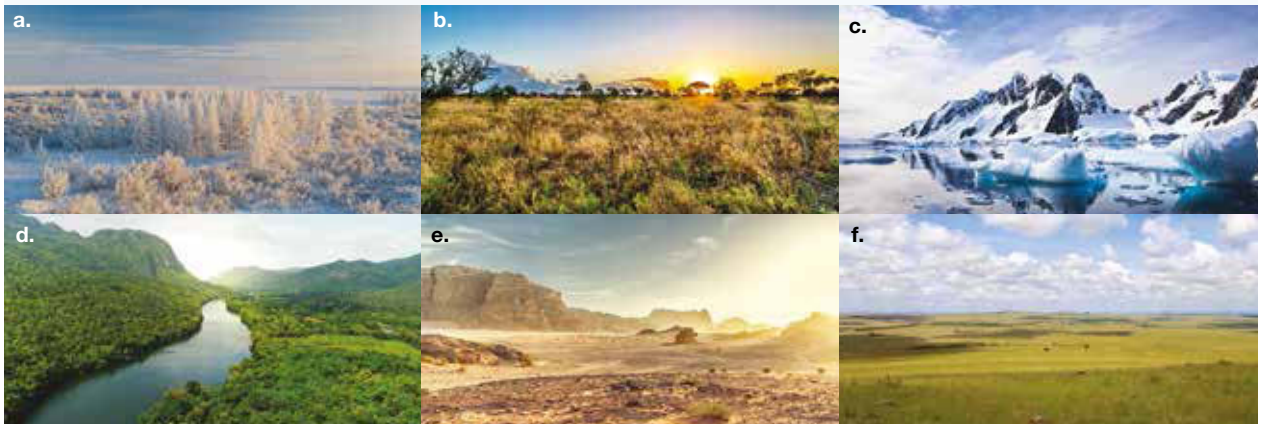

FIGURE 7.7 Examples of different types of biomes: **a.** tundra, **b.** savanna, **c.** polar, **d.** tropical forest, **e.** desert and **f.** temperate grassland

EXTENSION: Where did these words come from?

The names for the different spheres within the biosphere have a Greek base. They come from the words *atmos* ('vapour'), *hydra* ('water'), *lithos* ('stone') and *sphaira* ('globe' or 'ball'). These combine to make:

- atmosphere — vapour globe
- hydrosphere — water globe
- lithosphere — stone globe.

7.2.2 Earth's cycles

Within Earth's atmosphere, several cycles work together to support life. These include the carbon, nitrogen and phosphorus cycles.

The carbon cycle

Carbon is present in various forms within the biosphere. It can be found in the:

- hydrosphere, as dissolved carbon dioxide
- lithosphere, as coal or oil deposits and rocks such as limestone
- atmosphere, as methane or carbon dioxide
- living things, as proteins, carbohydrates or lipids.

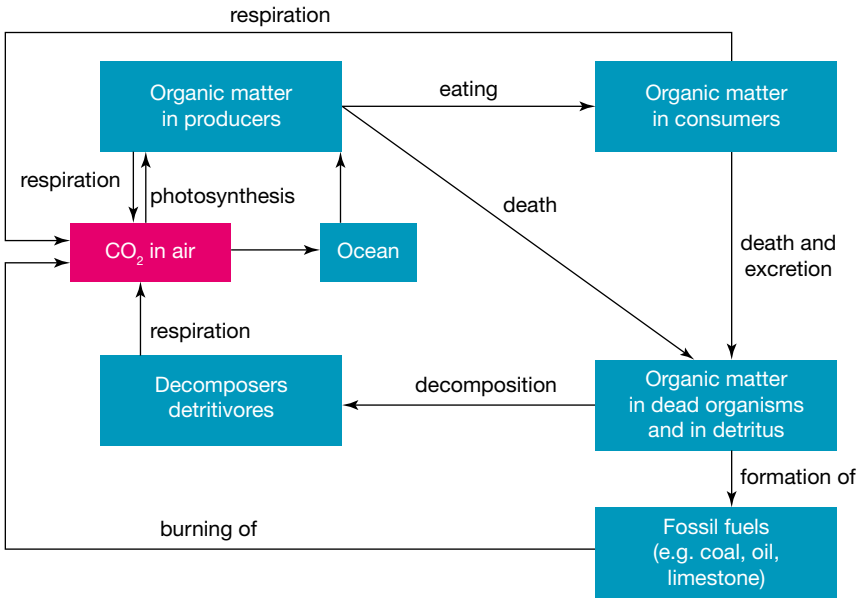

FIGURE 7.8 A simplified illustration of how carbon is cycled within an ecosystem

The carbon cycle models how carbon moves through the biosphere, as shown in figures 7.8 and 7.9. Carbon travels from the non-living atmosphere to living things when carbon dioxide is absorbed by photosynthetic organisms (such as plants). The processes of **photosynthesis** and **cellular respiration** are both vital in the cycling of carbon between different organisms.

photosynthesis food-making process in plants that takes place in chloroplasts, and uses carbon dioxide, water and energy from the Sun

cellular respiration the chemical reaction involving oxygen that moves the energy in glucose into the compound ATP

Each carbon reserve can only hold a certain amount of carbon and any changes in the cycle will result in carbon being shifted to other reservoirs, increasing or decreasing the amount in the reservoir. Carbon gases being released into the atmosphere results in warmer temperatures on Earth.

The production and use of carbon by the ecosystem is summarised in table 7.1.

TABLE 7.1 Main ways CO_2 is produced and used

Production of CO_2 in ecosystem	Uptake of CO_2 by ecosystem
Burning of fossil fuels	Ocean uptake
Cellular respiration by various organisms (including decomposers, consumers, producers and detritivores)	Photosynthesis (mainly by plants)

int-8101
ewbk-4835

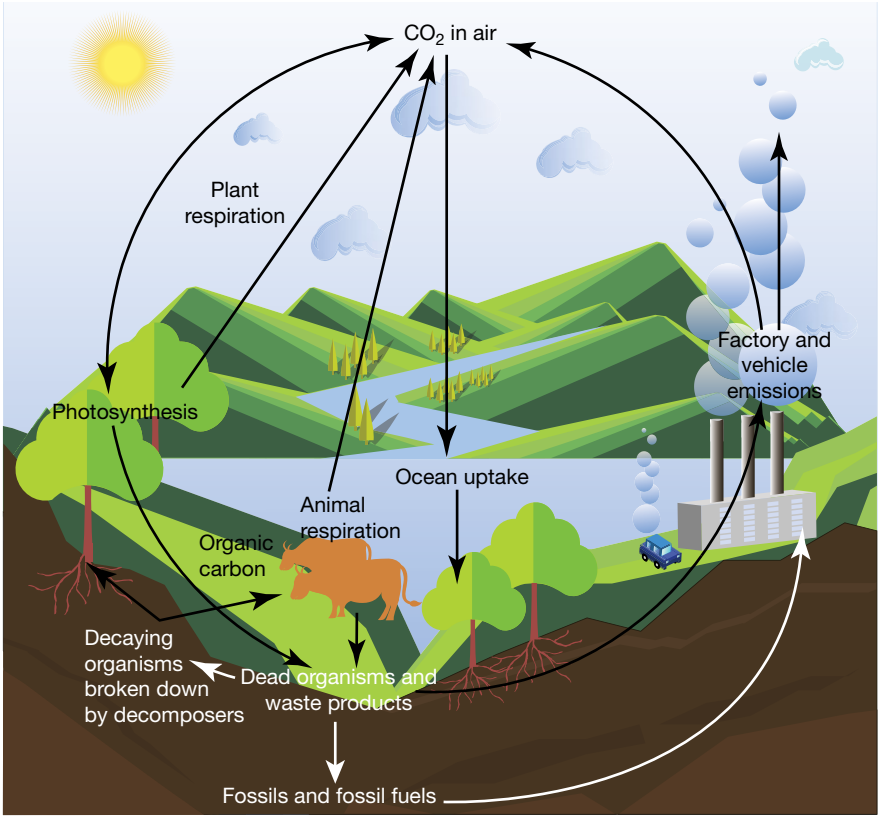

FIGURE 7.9 The simplified image of the carbon cycle

The nitrogen cycle

The nitrogen cycle models how nitrogen moves through the biosphere. Nitrogen is important because:

- in humans, our cells require it to make our DNA and proteins such as enzymes and hormones
- in plants, it is used to make chlorophyll, which is used by plants in the process of photosynthesis.

int-8102
ewbk-4837

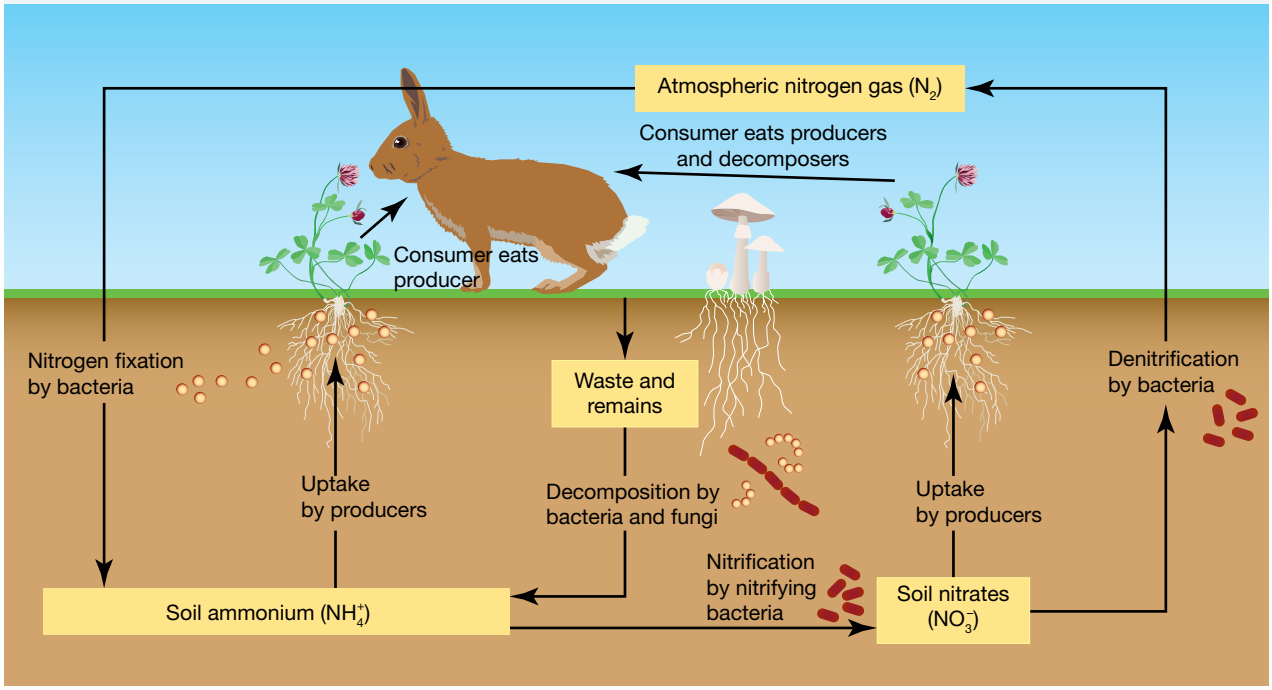

FIGURE 7.10 A simplified version of the nitrogen cycle

The phosphorus cycle

The phosphorus cycle models how phosphorus moves from the lithosphere to the hydrosphere and then through food chains and back. Phosphorus is a component of fertilisers, which is used on crops to improve production.

int-8103
ewbk-4839

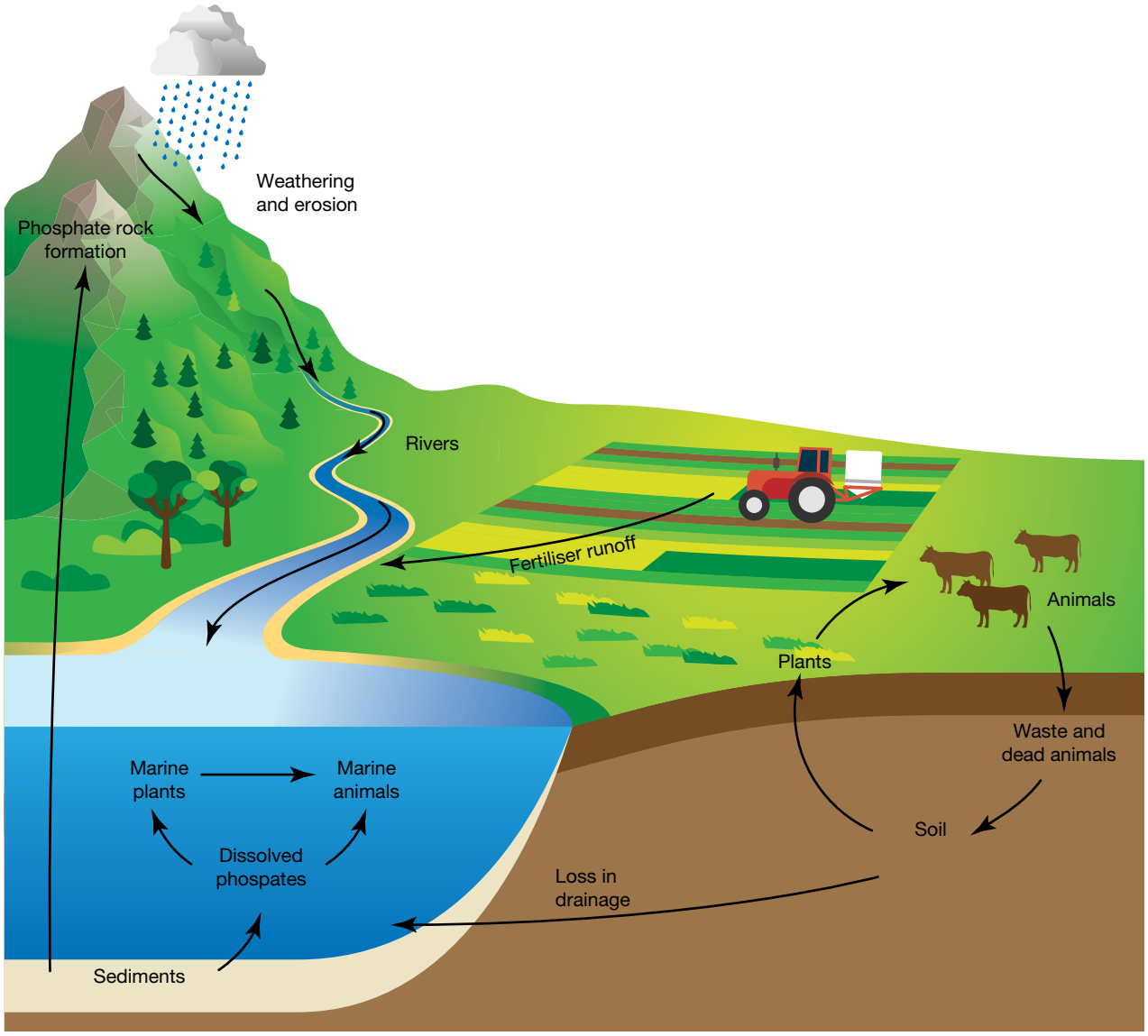

FIGURE 7.11 The phosphorus cycle

7.2.3 Human impact on Earth's cycles

With a greater focus on Earth's climate and human activities that have a detrimental effect on ecosystems and cycles, people are now finally understanding that changes need to be made before it's too late.

So what are the main factors that have a detrimental effect on our planet and its cycles?

Deforestation

Deforestation has a major impact on Earth's cycles. Humans clearing forests to build houses or produce food has many adverse effects. This:

- affects the different cycles — fewer trees alters how nitrogen, carbon, phosphorus and water are able to cycle through a system

deforestation the process of clearing trees to convert the land for other uses

- destroys ecosystems and leads to the extinction of animals and reduces biodiversity of species
- contributes to more carbon dioxide in the atmosphere
- reduces the amount of green space for people to enjoy
- increases the chance of **desertification** and the region becoming dry and arid (refer to the case study box 'The water cycle and desertification').

Mining

Mining for precious metals used in items such as mobile phones or for non-renewable energy sources such as coal requires land to be cleared (deforestation). This can be seen in figure 7.12. Mining also destroys rocks, which releases stored carbon. Consequently, this results in more carbon in the atmosphere.

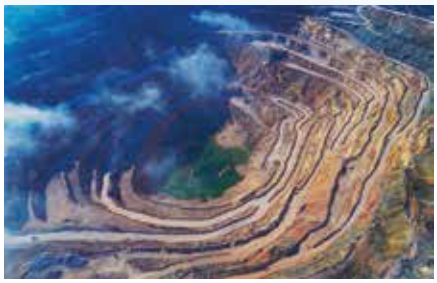

FIGURE 7.12 Bird's eye view of an opencast mining quarry

CFCs

CFCs (chlorofluorocarbons) are propellants in aerosols. They destroy ozone molecules in the stratosphere, allowing more damaging UV rays to get through (see figure 7.13).

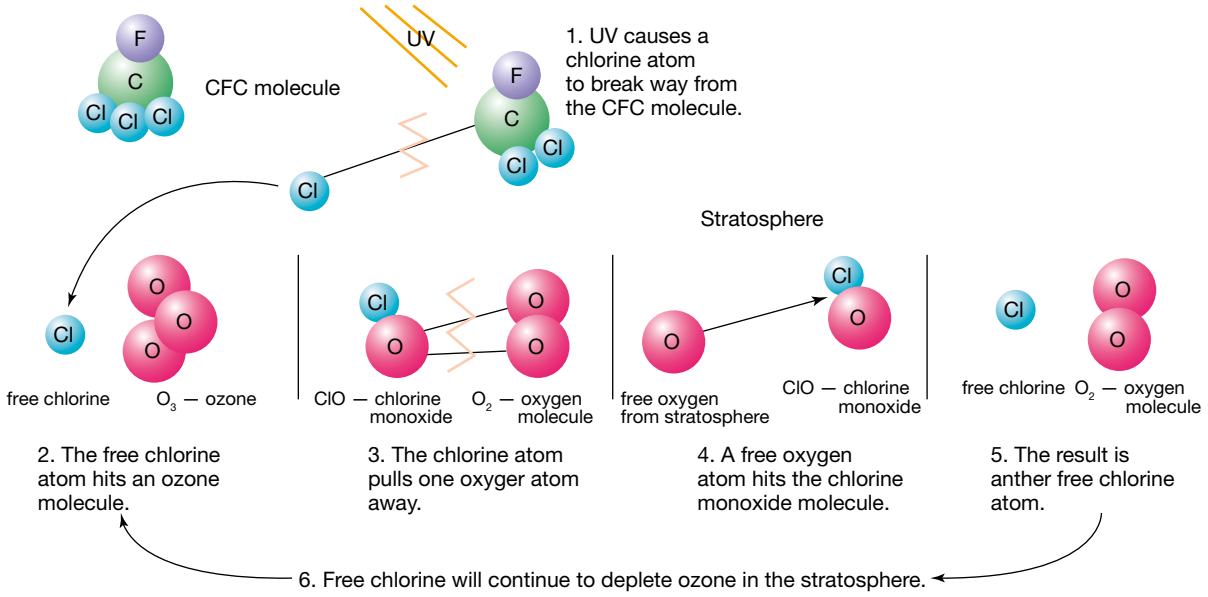

FIGURE 7.13 How CFCs break down and destroy ozone molecules

Increases in human population

An increase in human population creates demand for more food, which results in the need for more livestock, which in turn leads to increased deforestation and a reduction of nutrients in the soil.

More fertilisers are needed to enhance crop growth and excess nitrogen and phosphorus can end up in our water system, affecting the natural cycling of water, nitrogen and phosphorus. In some instances, this has led to eutrophication (an excess of minerals and nutrients, which induces excessive growth of algae leading to oxygen depletion in the water) and the death of organisms within those ecosystems. This algal growth is seen in figure 7.14.

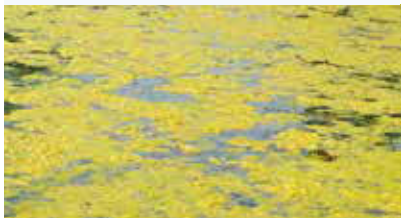

FIGURE 7.14 Algal bloom in freshwater due to eutrophication

desertification the process in which fertile regions become more dry and arid

Industrial wastes

Industrial wastes that contain nitrogen oxides have also been released into the atmosphere. Nitrogen oxide (known as nitrogen monoxide) and sulfur dioxide can react with water vapour to form nitric acid (HNO_3) and sulfuric acid (H_2SO_4) respectively and then leave the atmosphere via the water cycle as **acid rain**. This process is shown in figure 7.15a. This can change the acidity of water systems, resulting in the death of organisms, shown in figure 7.15b.

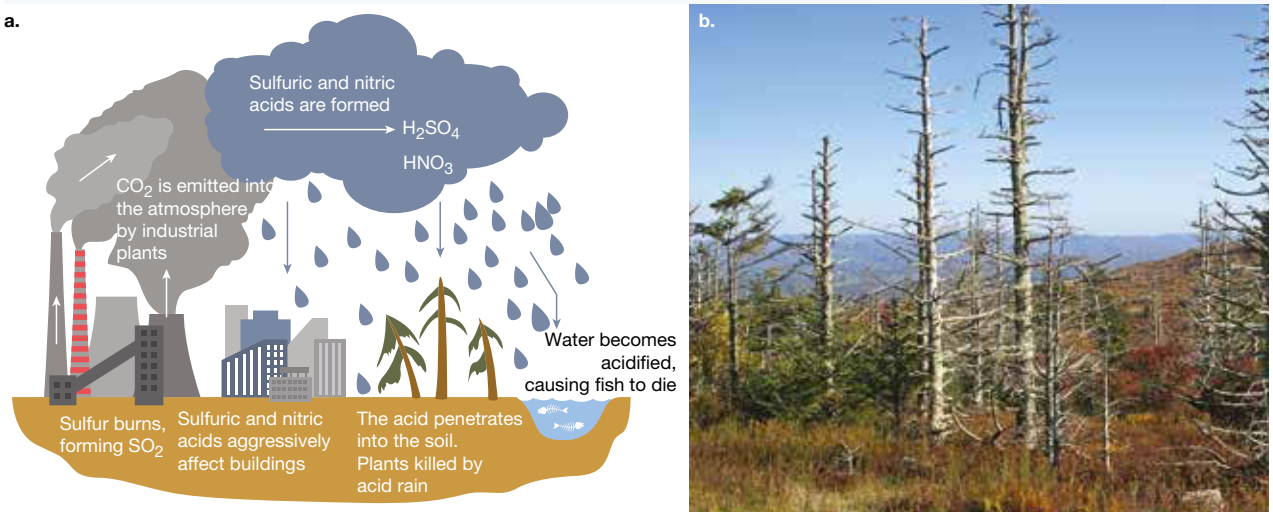

FIGURE 7.15 a. How acid rain is produced **b.** The effects of acid rain on trees

Travel

Humans also need to get around, whether internationally or locally, and this often involves the use of aeroplanes and cars. As these transport options burn petrol (a carbon-based product), carbon dioxide is released and added to the atmosphere.

Increased levels of carbon dioxide have also led to increased global temperatures, which evidence suggests is resulting in melting icecaps, rising sea levels and unusual weather patterns. These events may threaten the different cycles in the atmosphere and the survival of organisms in many ecosystems. Climate change events with be further explored in subtopic 7.4.

acid rain rainwater, snow or fog that contains dissolved chemicals that make it acidic

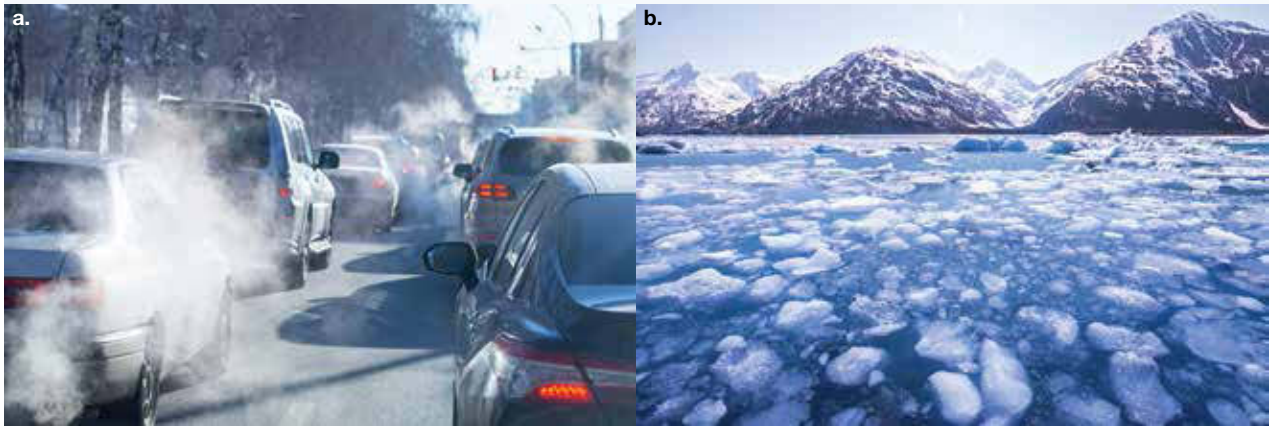

FIGURE 7.16 a. Cars release carbon dioxide when they burn petrol and diesel. **b.** Increased greenhouse gases may result in melting icecaps.

CASE STUDY: The water cycle and desertification

When you think of desertification, you likely think of sand dunes, infertile land, dry, hot and inhospitable places. However, this is not to be mistaken as a desert biome.

Desertification usually occurs when the soil has been changed in such a way that water can no longer penetrate to the roots of the plants below. This can be caused by the over-farming and over-grazing of land, fire or severe drought. If the land cannot recover from these changes (even after the problem has been removed), it is classified as desertified. In these situations, the water cycle can be permanently disrupted. This occurred significantly in the Sahel region in Africa, as shown in figure 7.17b, from the late 1990s, leading to the loss of fertile land.

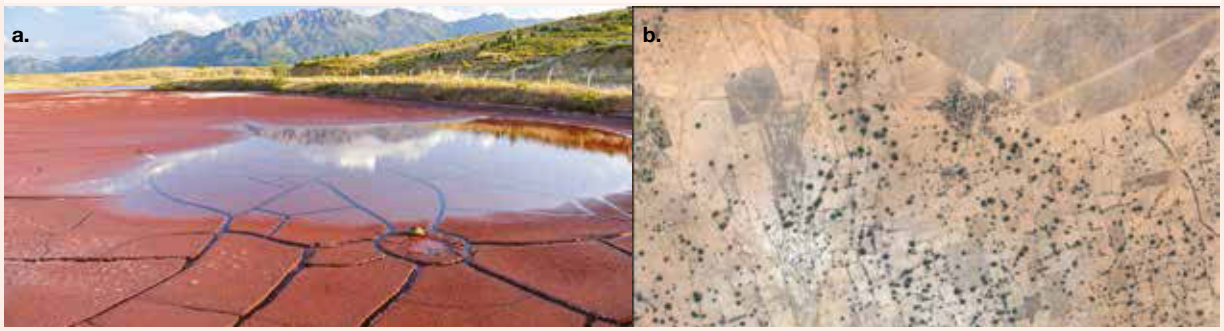

FIGURE 7.17 **a.** The effects of desertification on land **b.** An image of Mali (in the Sahel region in West Africa), 9 June 2000

Scientists can identify possible desertification by looking at rainfall and plant growth over time (see figure 7.18). This allows them to observe times of not just severe drought, but the impact this has on vegetation.

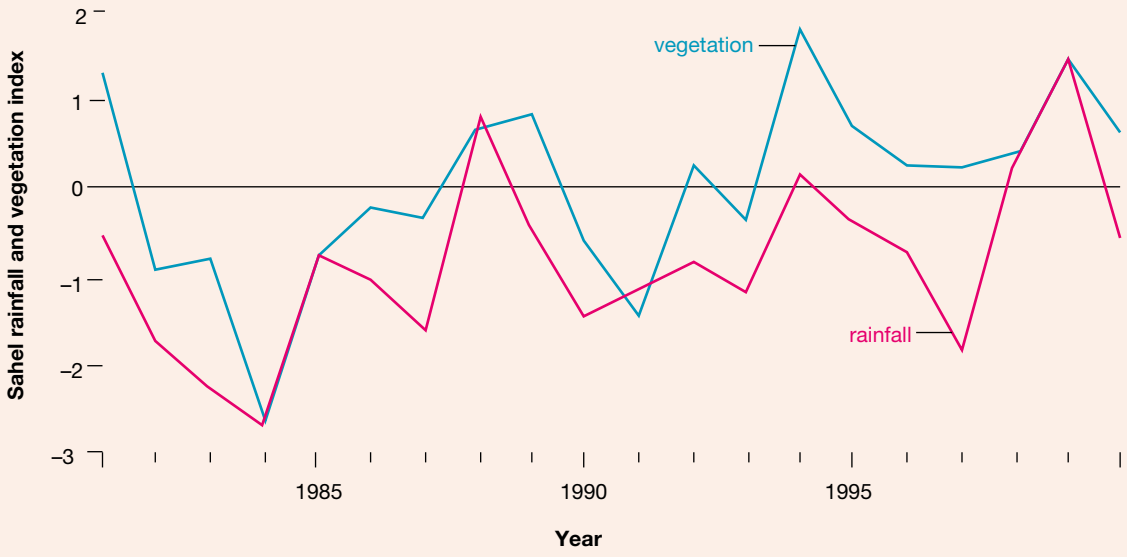

FIGURE 7.18 Rainfall records and vegetation measurements for the Sahel from 1981 to 2000. This shows the fluctuations from an average expected reading and the drop in rainfall and vegetation in the late 1990s.

elog-0568

INVESTIGATION 7.1

Effect of deforestation

Aim

To explore how deforestation affects the water cycle

Materials

- plants (any small plant will work)
- glass jars (large enough that multiple plants can sit in soil)
- lid or cling wrap to cover glass jar
- soil
- water

Method

1. Write a clear hypothesis for the investigation.
2. Fill two glass jars halfway with soil, ensuring the soil has adequate water and nutrients.
3. In one jar, plant around six to seven plants in the soil.
4. In the other jar, plant only one or two plants.
5. Seal the jars and observe what happens.

Results

Construct a table and note down your observations. You should note down the observations every day for approximately two weeks.

Discussion

1. Identify variables you controlled between the two trials.
2. Describe any errors that occurred in your investigation and how these may be improved.
3. Write four sentences explaining how deforestation can affect an ecosystem.

Conclusion

Write a conclusion for your investigation that links back to your aim and hypothesis.

elog-0570

INVESTIGATION 7.2

Effect of acid rain on plants

Aim

To investigate how acid rain affects plants

Materials

- plants in soil
- low concentration acid (0.01 mol L^{-1} HCl)
- water
- measuring tape

Method

1. Write a clear hypothesis for the investigation.
2. Regularly water one plant with just water.
3. Regularly water the second plant with water and low concentration acid.
4. Observe what happens and record your findings.

Results

Construct a table and note down your observations. You should note down observations every day for approximately two weeks.

Discussion

1. Identify the dependent and independent variables in this investigation.
2. Describe how acid rain forms normally.
3. Does acid affect the growth of a plant? Justify your response using data from your investigation.

Conclusion

Write a conclusion for your investigation that links back to your aim and hypothesis.

EXTENSION: Will planting more trees solve our problems?

Visit the **Australian State of the Environment: Land clearing** weblink and read through the information about land clearing (or research your own information about land clearing and deforestation in Australia) and answer the following questions.

1. Carefully examine the graph showing total deforestation, provided in the weblink.
   a. How has deforestation in Australia changed over the year? Describe any patterns observed.
   b. The period from 2010 to 2014 had the smallest amount of deforestation. Explain why.
2. Using figure LAN9 from the weblink ('2011 Percentage of Australia's native vegetation remaining, by agroclimatic region'), is it possible that parts of Australia are experiencing desertification? What other information would you need in order to confirm if it is happening or not?
3. Would planting more trees solve the issue of deforestation? Justify your reasoning.

on Resources

eWorkbooks	Recycling carbon (ewbk-4841) Cycles in nature (ewbk-4843)
Video eLessons	Removing algae from a waterway (eles-2731) Excessive clearing and deforestation (eles-2905)
Interactivity	Lake Urmia in 1998 and in 2011 (int-5605)
Weblinks	Australian State of the Environment: Land clearing WWF Footprint Calculator
assesson	Additional automatically marked question sets

7.2 Exercise

learnon

To answer questions online and to receive **immediate feedback** and **sample responses** for every question, go to your learnON title at www.jacplus.com.au.

Select your pathway

LEVEL 1	LEVEL 2	LEVEL 3
Questions 1, 3, 5, 7, 9, 12, 14	Questions 2, 4, 6, 10, 13, 15, 17	Questions 8, 11, 16, 18, 19, 20, 21

Remember and understand

1. Identify the term used for the life-support system of our planet.
2. Identify the missing terms to complete the sentence.
   The _____ consists of the atmosphere, lithosphere, hydrosphere and biota (living things), the _____ between them, and the _____ energy of the Sun, and is considered to be the _____ system of our planet.
3. Match the part of the biosphere with its description.

Term	Description
a. Atmosphere	A. Includes humus in soil, rocks (e.g. limestone), coal and oil
b. Lithosphere	B. Includes organic compounds: carbohydrates, lipids, proteins
c. Hydrosphere	C. Includes water and dissolved carbon dioxide
d. Biota	D. Includes oxygen, methane, carbon dioxide and ozone

4. Identify if the following statement is true or false, providing reasons for your response:
   Depleted areas of the ozone layer can result smaller amounts of damaging UV rays getting through, hence protecting living organisms.
5. Identify where the ozone layer is situated in the atmosphere, and summarise its importance.
6. Describe how acid rain forms and the effects it may have.
7. Name four gases that you would find in the atmosphere.
8. Explain how the water, carbon, nitrogen and phosphorus cycles are linked to the biosphere.
9. List the criteria used to divide regions into biomes.

Apply and analyse

10. Clearly outline how excessive clearing and deforestation impacts the different cycles.
11. For each of the cycles, identify where and how the non-living parts of the biosphere (atmosphere, lithosphere and hydrosphere) and the living parts (biota) interact in the following.
    a. Carbon cycle
    b. Nitrogen cycle
    c. Phosphorus cycle
    d. Water cycle
12. Suggest why an increase in CFCs in the atmosphere is of concern. Based on this, what recommendations would you have on the use of CFCs?
13. Provide examples of two environmental factors that contribute to the type of biome that exists in a particular area. Explain how each contributes to the type of biome.
14. a. Suggest how photosynthesis and cellular respiration link to the carbon cycle.
    b. With respect to these processes, explain how an increasing population would affect these cycles.
15. a.

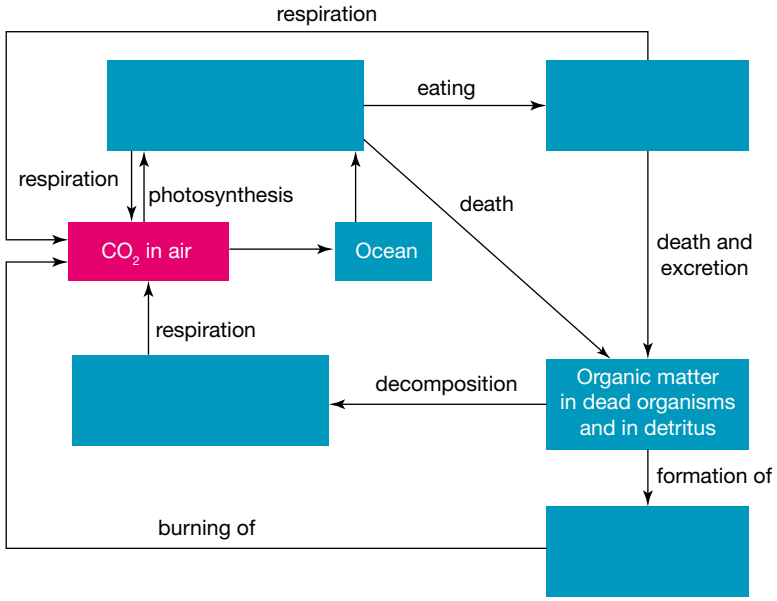

Label the following figure of a simplified view of the carbon cycle using the following terms:
    Decomposers and detritivores, Fossil fuels, Organic matter in consumers, Organic matter in producers.

   b. Describe the effect on the carbon cycle if decomposers and detritivores were removed from the ecosystem.

16.

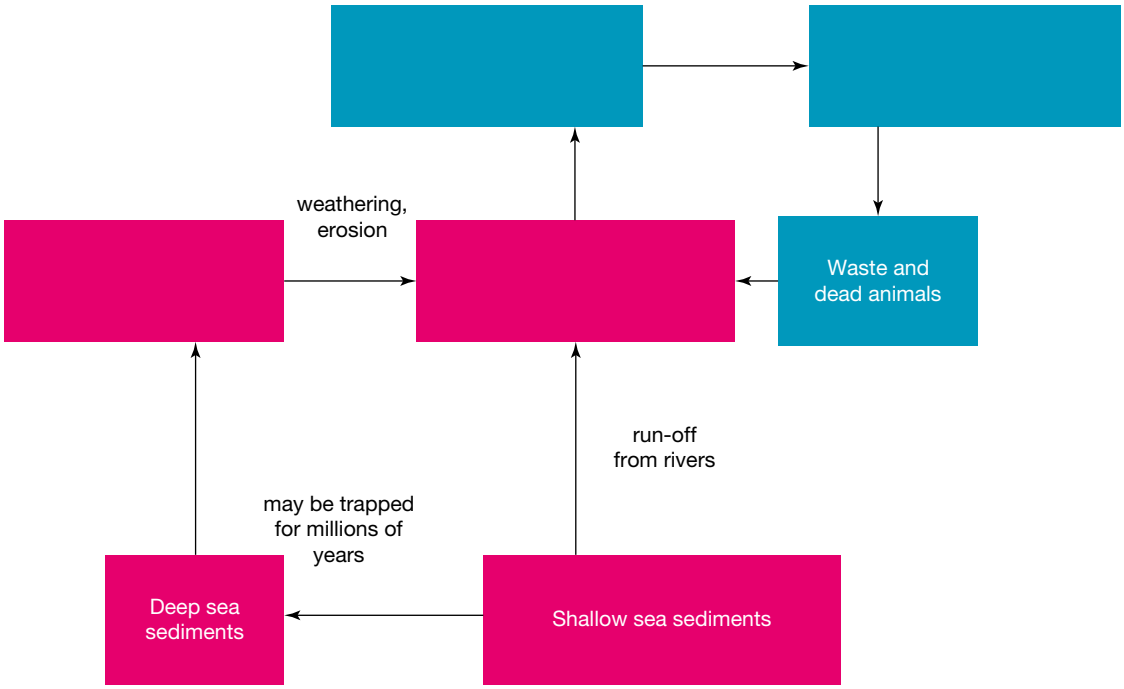

Label the following figure of a simplified view of the phosphorus cycle using the following terms: Animal proteins, Phosphate in rocks, Plant protein, Dissolved phosphate in soil and water.

Evaluate and create

17. Research and produce a report on the effects of human activity on the following.
    a. Atmosphere
    b. Lithosphere
    c. Hydrosphere
    d. Carbon cycle
    e. Nitrogen and phosphorus cycles
18. SIS a. Construct a simple flowchart outlining the nitrogen cycle. Ensure you include nitrifying, denitrifying and nitrogen fixing bacteria in your flowchart.
    b. An individual is exploring the amount of nitrates and ammonium needed in the soil to maximise plant growth. Summarise an experiment (with reference to the nitrogen cycle) that will allow for this to be investigated.
19. SIS Use the provided weblink for the **WWF Footprint Calculator** to complete the following.
    a. Hypothesise how many Earths would be required to sustain your current lifestyle.
    b. Answer each question on the calculator to the best of your ability, adding details to improve the accuracy of your footprint. Explain the outcome of your footprint after entering all your data. Do you think this is an accurate representation of your footprint?
    c. Identify ways you could reduce your footprint so that fewer Earths would be required.
    d. Is it possible for the answers in part c. to be implemented by the rest of society? Justify your reasoning.
    e. Scientists like to formulate questions to investigate scientifically in the hope of discovering new ways to reduce carbon and greenhouse emissions. Formulate two questions you would want to investigate as a scientist, identify how you would collect the information required, and what you would need to find out to help answer the question.

20.

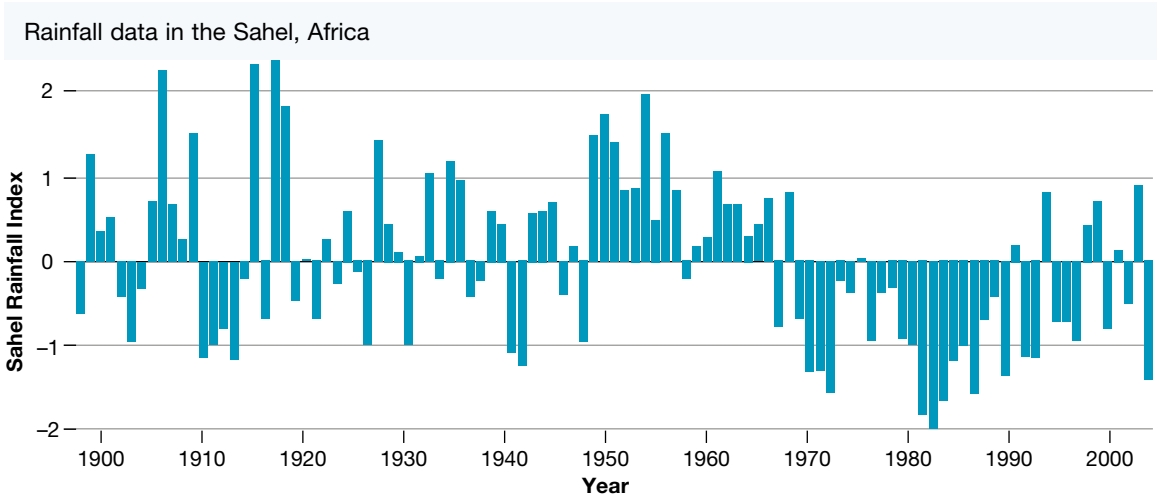

Refer back to figure 7.18 and the following figure showing rainfall data from Sahel in Africa.

a. Is the Sahel becoming desertified? Justify your reasoning.
b. Is it possible for other factors to be affecting the rainfall and vegetation growth? Explain.

21. SIS By recording rainfall data, scientists can analyse this data to identify changes to rainfall in various areas.
a. Research climate data online and compare the rainfalls for one city and one country town and copy the graphs into a document to analyse.
b. Identify any similarities, differences or trends in the graphs for the city and country town.
c. Was data not recorded during any time frames? Why?
d. Why would differences in the rainfall occur in these two areas?

Fully worked solutions and sample responses are available in your digital formats.

7.3 Climate patterns

LEARNING INTENTION

At the end of this subtopic you will be able to explain factors that influence Earth's climate, and describe how climate change will affect ocean currents and wind patterns.

7.3.1 Influences of the variation of Earth's climate

The Earth's climate is always changing. It always has and always will. So why has climate change become the single most important issue for so many people in the twenty-first century?

The variation of climate over the Earth's surface is largely the result of three major influences.

1. The tilt of the Earth's axis and the amount of energy from the Sun reaching the surface

Because the Earth is almost spherical in shape, the energy from the Sun that reaches the Earth's surface is spread over a larger area in the polar regions than near the equator. Polar regions will experience up to six months with little or no radiation from the Sun, while the region around the equator will always be warm because it experiences the same amount of radiation all year round. It is the difference in surface temperature between the poles and the tropics that causes the movement of air that we know as wind.

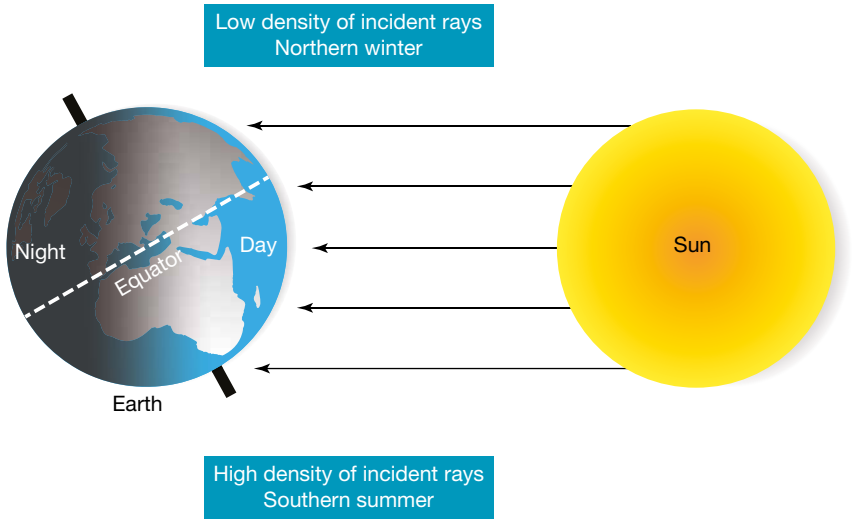

FIGURE 7.19 The shape and tilt of the Earth affects the distribution of the Sun's radiation.

elog-0572

INVESTIGATION 7.3

Exploring the axis tilt of the Earth

Aim

To investigate how the tilt of the Earth affects the Sun reaching the surface

Materials

- a ball
- ruler
- infrared thermometer
- protractor
- heat lamp

Method

1. Hold the ball and, using a heat lamp, shine the light directly onto the ball, holding the lamp approximately 10 cm away. Record the temperature of the surface of the ball.
2. Adjust the angle of the ball and measure the angle from the horizontal. Shine the light on the ball and record the temperature.
3. Continue adjusting the angle of the light shining on the ball.

Results

Copy and complete the following table (adding additional rows if required).

TABLE The surface temperature of a ball at different angles

Angle	Surface temperature

Discussion

1. Identify the independent and dependent variables in this investigation.
2. This is a model of how light from the Sun shines on the Earth. Describe some limitations of this model.
3. Summarise your findings and relate this to the axis of the Earth and climate.
4. Explain three improvements that could be made to improve the accuracy of the investigation.

Conclusion

Write a conclusion for your investigation, outlining how the tilt of the Earth affects the Sun reaching the surface.

2. The differing abilities of land and water to absorb and emit radiant heat

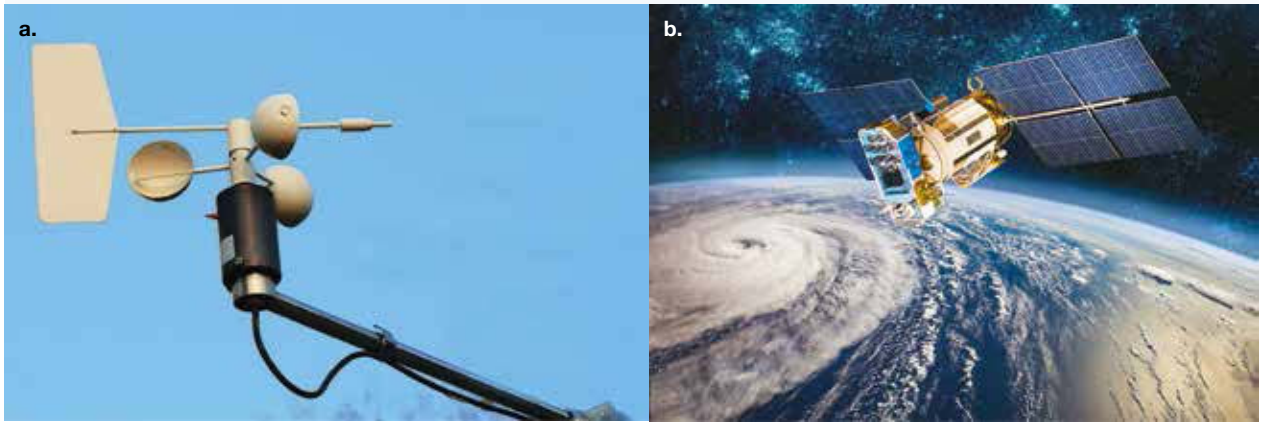

During daylight hours the land absorbs **radiant heat** from the Sun more quickly than water. At night, heat is radiated from the land more quickly than from the water. As a result, the ocean temperature changes less on a daily basis than air and land temperatures, and coastal climates are protected from the high and low temperature extremes of inland climates. Weather stations and space satellites can collect data to allow for these differences to be measured (see figure 7.20).

FIGURE 7.20 **a.** Weather stations contain devices such as a thermometer to measure temperature, a barometer to measure atmospheric pressure, a hydrometer to measure humidity, an anemometer to measure wind speed and a wind vane to measure wind direction. **b.** Some of this information can also be collected from space, using space satellites to monitor weather from Earth's orbit.

3. The features of the land

The temperature of the part of the atmosphere that contains the Earth's land masses decreases with increased height above sea level. In addition, mountain ranges have a dramatic effect on the climate of nearby regions. They can block the path of wind blowing towards them, forcing the air to move quickly upwards to form almost permanent clouds, as water vapour in the air condenses quickly.

Other features of the land that affect climate include:

- Sandy soils reflect more energy from the Sun than dark, fertile soils.
- Fresh snow reflects up to 90 per cent of the Sun's energy that reaches it.
- Heavily vegetated areas absorb much more of the Sun's radiation than bare land because plants use it to photosynthesise.

7.3.2 Climate patterns and climate change

Climate change also affects ocean currents and wind patterns, impacting the way that these circulate.

Ocean currents

The water in the Earth's oceans is constantly moving in currents. Ocean currents are the result of the Earth's rotation and the temperature difference between the tropics and poles.

- Warm surface water near the equator sinks and cools as it moves towards the poles, while the cold water in polar regions rises and warms as it moves towards the equator.

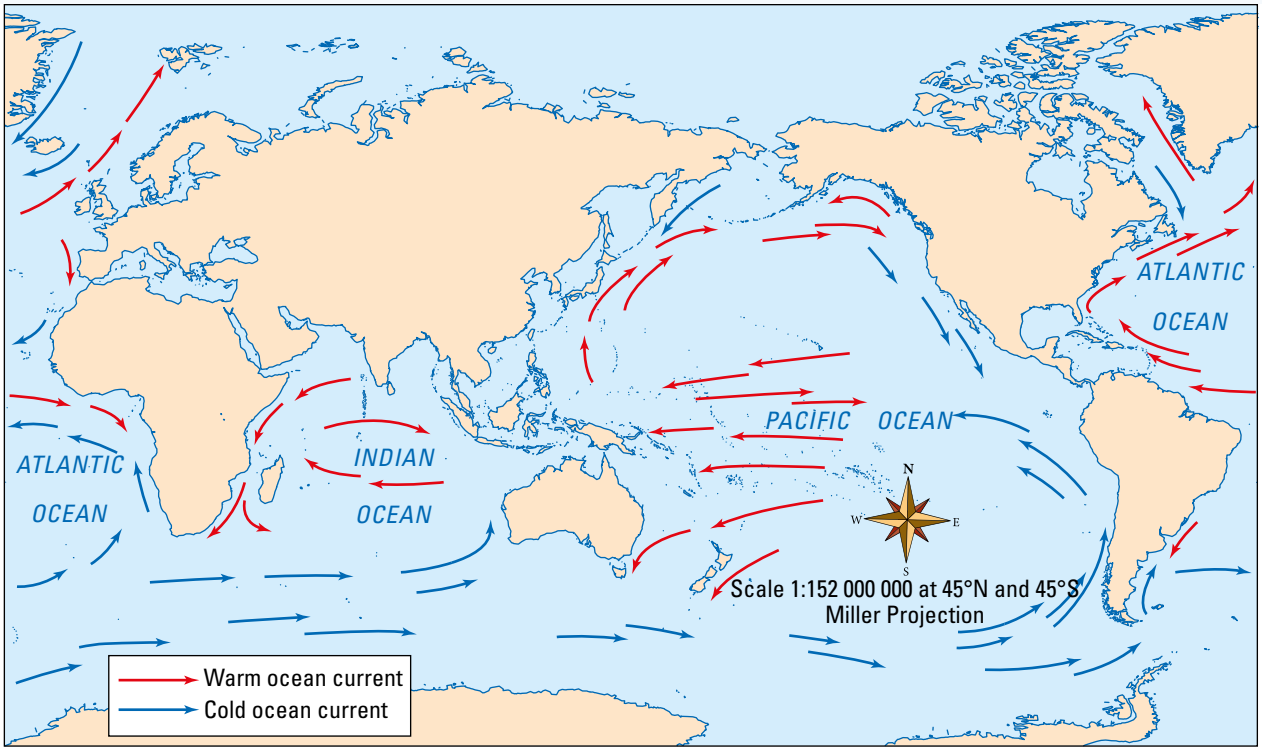

FIGURE 7.21 The movement of ocean currents

- Warm and cold ocean currents (shown in figure 7.21) move huge volumes of water past coastal regions and have a major influence on their climate. The Gulf Stream, for example, carries warm water from the equator into the North Atlantic Ocean, keeping Great Britain, Norway and Iceland warmer than other regions at similar latitudes. Cold water currents cool coastal regions that would otherwise be hot.

radiant heat heat transferred by radiation, such as from the Sun to the Earth

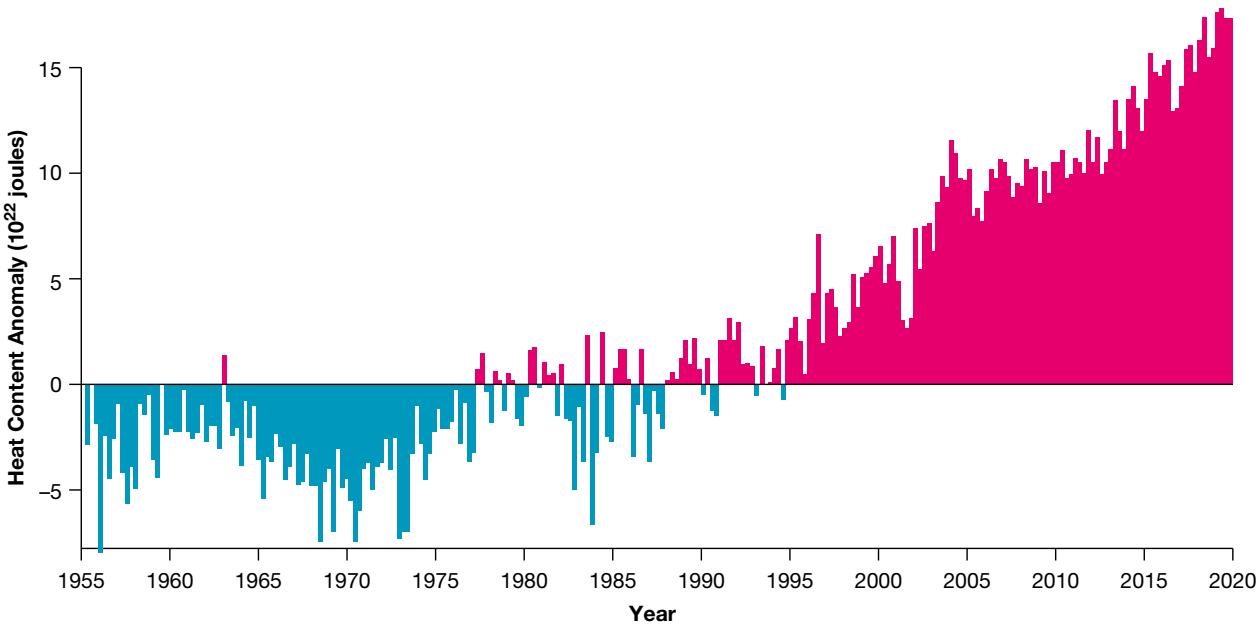

FIGURE 7.22 Changes in the long-term average global ocean heat content, 1955 to 2020

Due to the levels of carbon dioxide presently in the atmosphere, the heat trapped by carbon dioxide is absorbed by the ocean, causing oceanic temperatures to rise (see figure 7.22). This warmer body of water affects the movement of ocean currents, which currently counteracts the uneven distribution of solar radiation on Earth's surface.

The currents around Australia

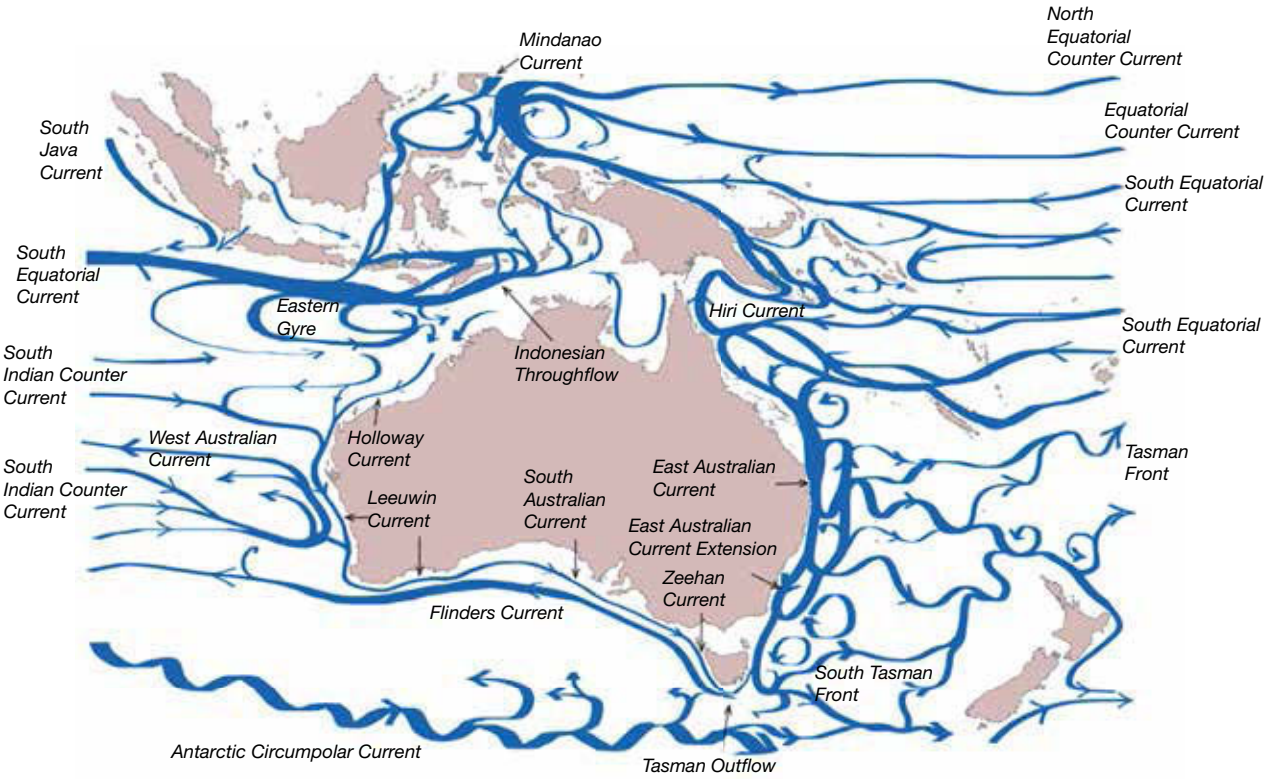

FIGURE 7.23 Surface currents around Australia

Around Australia, major currents circulate hot and cold water in the ocean (see figure 7.23).

The three major currents that influence Australia's marine environment are:

- the East Australian Current
- the Indonesian Throughflow
- the Leeuwin Current.

These currents help:

- redistribute heat between the ocean and the atmosphere
- redistribute heat from warmer regions to the cooler regions of the globe.

convection currents process of heat transfer in gases and liquids in which lighter and hotter materials rise, and cooler and denser materials sink

Changes in these currents have led to marine heatwaves in the south-east Indian Ocean in 2010–11 and in eastern Tasmania during 2015–16. These changes have also affected the exchange of water between the open ocean and in-shore regions, altering the nutrients of the water.

Wind

The differences in surface temperature between the poles and the tropics cause the large-scale **convection currents** that create wind. Cold air near the poles sinks and moves towards the equator, and hot air near the equator rises and moves towards the poles.

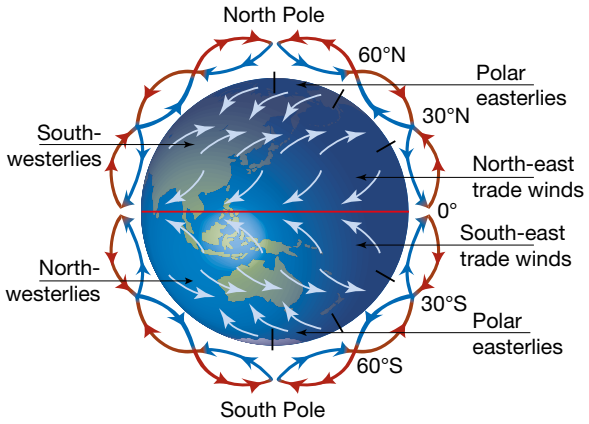

FIGURE 7.24 Convection currents of cool and warm air around the globe.

Figure 7.24 shows the effects of these convection currents during March and September, when the Sun is directly over the equator.

The winds shown are called **prevailing winds** and are generally those most frequently observed in each region. The direction of prevailing winds is complicated by:

- latitude
- the rotation of the Earth about its own axis, the tilt of the Earth's axis and the Earth's orbit around the Sun
- friction caused by the land surface
- ocean currents
- local variations in air pressure and temperature
- variations in water and land temperature
- altitude.

The wind direction in turn influences air temperatures. For example, during the Australian summer, regions along most of the south coast experience high temperatures when the northerly winds bring in hot and dry air from above the land to the north. The same regions can experience cold southerly winds, which bring in cool and damp air from above the oceans to the south.

prevailing winds winds most frequently observed in each region of the Earth

on Resources

Video eLesson Weather station (eles-2733)

Interactivities Surface energy distribution (int-5882)
Wind patterns (int-5883)

assesson Additional automatically marked questions sets

7.3 Exercise

learnon

To answer questions online and to receive **immediate feedback** and **sample responses** for every question, go to your learnON title at www.jacplus.com.au.

Select your pathway

LEVEL 1	LEVEL 2	LEVEL 3
Questions	Questions	Questions
1, 3, 4	2, 5, 8, 9, 11	6, 7, 10, 12

Remember and understand

1. List three major factors that influence the variation of climate over the Earth's surface.
2. What causes the large-scale convection currents in the air that create prevailing winds?
3. Identify if the following statement is true or false, providing reasons for your response:
   The tilt of the Earth's axis results in the polar regions receiving little or no solar radiation for six months of each year.
4. List five factors that determine the wind direction at any given time or place.
5. Outline the causes of warm and cold ocean currents.

Apply and analyse

6. Explain why Great Britain, Norway and Iceland experience warmer climates than other regions at similar latitudes.
7. a. Explain ways in which the type of soil may influence the climate of a region.
   b. Describe the relationship between this and the climate in the area you live.

8. SIS Carefully examine the following table.

TABLE The different temperatures and precipitation for different vegetation types

Vegetation type	Mean annual temperature (°C)	Mean annual precipitation (cm)
Tundra	–15–5	0–100
Northen coniferous forests	–5–0	50–150
Mediterranean	–4–17	0–60
Grassland	3–18	50–100
Temperate deciduous forest	3–19	50–300
Desert	–5–30	0–50
Savanna	17–30	50–200
Tropical forests	18–30	100–450

Identify the type of vegetation that you would most expect to find in an environment with the following.

a. A mean annual temperature between 0 °C and 15 °C and a mean annual rainfall around 50–100 cm
b. A mean annual temperature between 20 °C and 28 °C and a mean annual rainfall around 250–400 cm
c. A mean annual temperature between 20 °C and 28 °C and a mean annual rainfall around 20–30 cm
d. A mean annual temperature between –15 °C and –5 °C and a mean annual rainfall around 80 cm
e. A mean annual temperature between –4 °C and 0 °C and a mean annual rainfall around 100–150 cm

9. Explain why the average temperature of the Earth's atmosphere was constantly changing for millions of years before humans existed.
10. Identify which currents are likely to have an effect on the climate in Victoria. Outline what impact these may have.

Evaluate and create

11. SIS Research, discuss and reflect on each of the following statements about climate change and state your own opinion.
    a. Australia has vast resources of coal, much of which is exported. The Australian coal industry provides employment and other benefits for the economy. If targets for the reduction of global emissions are high enough to damage the Australian coal industry, the government should not agree to them.
    b. Developing countries that have little or no industry have not contributed to global warming. These countries should be allowed to increase their carbon dioxide emissions so that they can develop industries and improve their living standards.
12. SIS
    a. Find out the mean annual temperature and mean annual rainfall of your local environment. Using the table from question 8, what type of vegetation would you expect to find there? Is this the case? If it is not, suggest possible reasons for the difference.
    b. Find out what climate change is predicted to occur in your local area due to global warming. Which vegetation would be best suited to this type of environment?

Fully worked solutions and sample responses are available in your digital formats.

7.4 Climate change

LEARNING INTENTION

At the end of this subtopic you will be able to describe climate change and the enhanced greenhouse effect, and explain the underlying causes of these changes.

7.4.1 Enhanced greenhouse effect

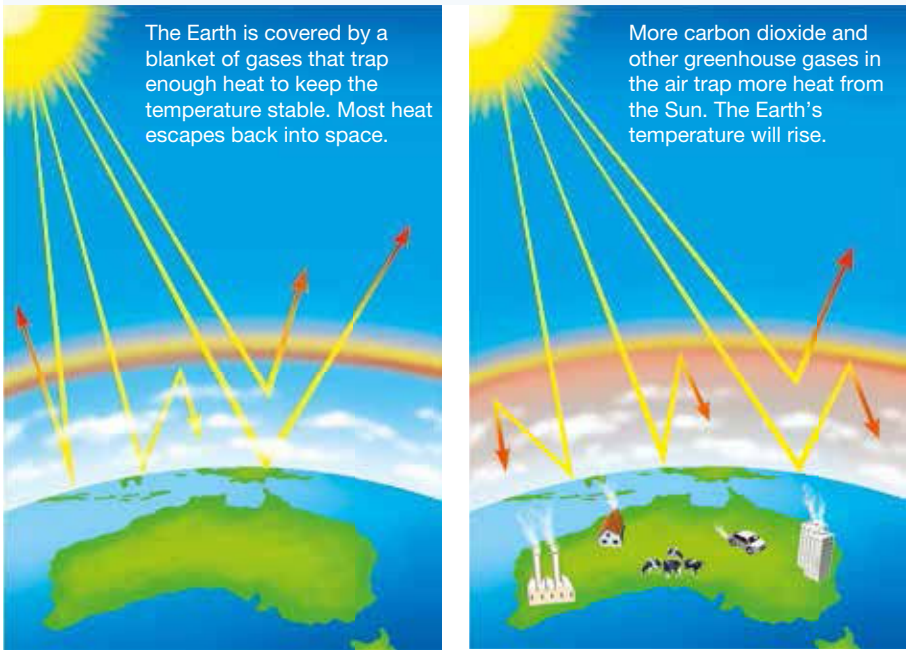

FIGURE 7.25 Greenhouse gases and the enhanced greenhouse effect

Earth's atmosphere acts like a giant invisible blanket that keeps temperatures on our planet's surface within a range that supports life. Within the atmosphere, greenhouse gases trap some of the energy leaving the Earth's surface to help maintain these warm temperatures. The maintenance of Earth's temperatures by these atmospheric gases is called the **greenhouse effect**.

What's the problem?

Global temperatures have been increasing and are expected to continue to increase at an accelerated rate. The observed rise in the average near-surface temperature of Earth is known as **global warming**. This has resulted in melting icecaps, rising sea levels, increased coastal flooding, unusual weather patterns and ocean currents, and consequent threats to the survival of many organisms.

What's the cause?

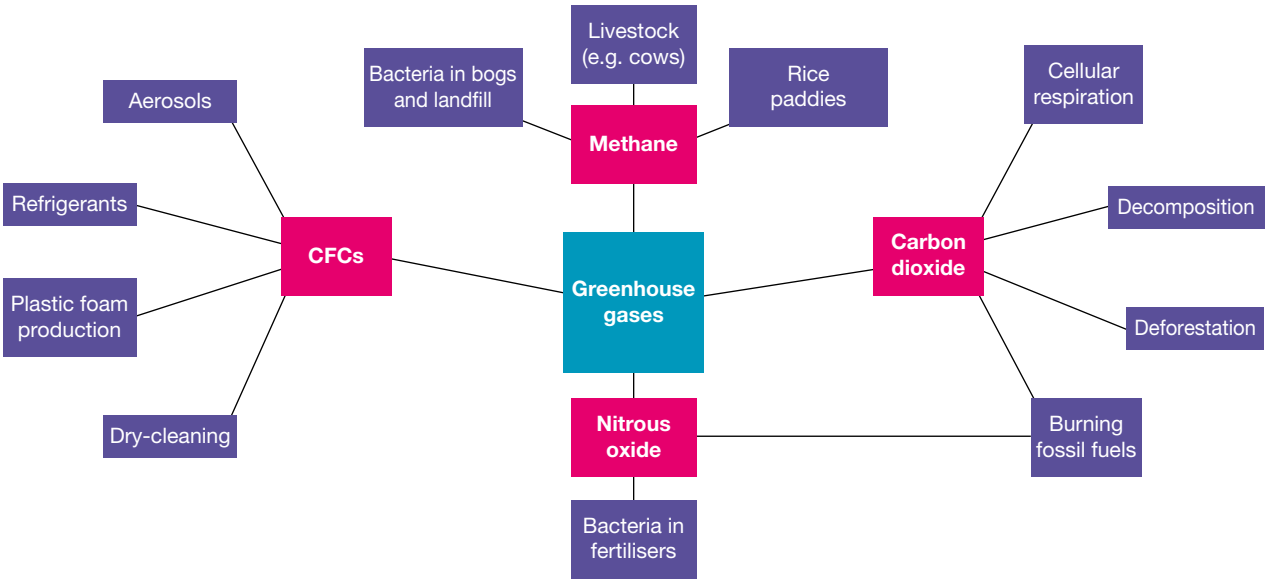

FIGURE 7.26 Some sources of greenhouse gases

Scientists assert that our increased and growing dependence on fossil fuels since the Industrial Revolution of the nineteenth century is a major cause of global warming. They argue that burning fossil fuels such as coal and oil has resulted in increased levels of **greenhouse gases** (such as nitrous oxide and carbon dioxide) in our atmosphere that are trapping heat, causing the atmosphere to heat up. This is referred to as the **enhanced greenhouse effect**, shown in figure 7.25. Some sources of these human-produced greenhouse gases are shown in figure 7.26.

Grazing animals such as cattle and sheep produce large amounts of methane as a waste product. Methane is another powerful greenhouse gas and is also produced by the action of bacteria that live in **landfills** and soils used for crop production.

greenhouse effect a natural effect of the Earth's atmosphere trapping heat, which keeps the Earth's temperature stable

global warming the observed rise in the average near-surface temperature of the Earth

greenhouse gases gases found in the atmosphere that contribute to the greenhouse effect, trapping the Sun's heat

enhanced greenhouse effect an intensification of the greenhouse effect caused by an increase in greenhouse gases in the atmosphere

landfills areas set aside for the dumping of rubbish

int-5884

Much of the nitrous oxide in the atmosphere is produced by the action of bacteria on fertilised soil and the urine of grazing animals.

Carbon emissions

Photosynthesis and cellular respiration

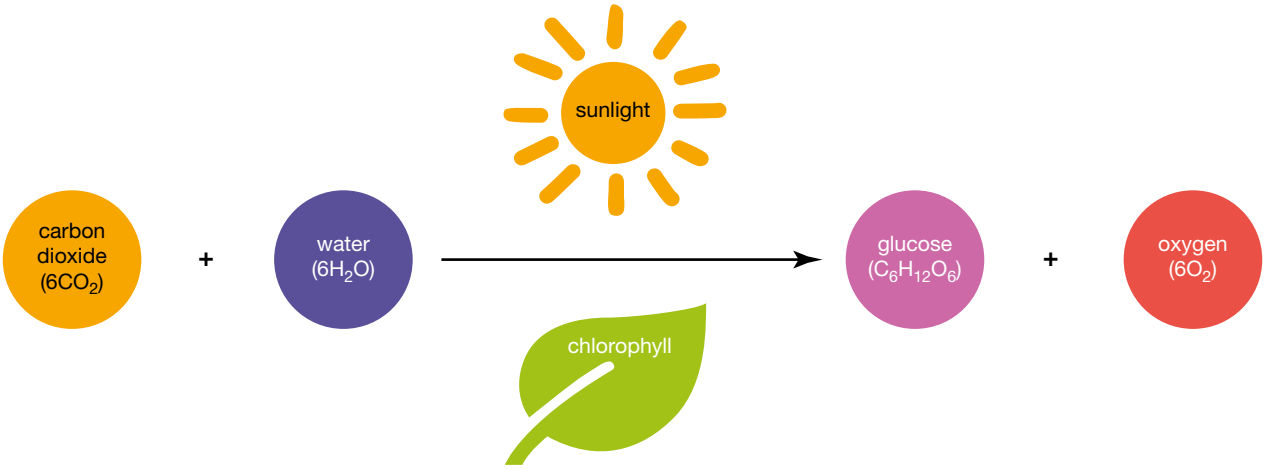

FIGURE 7.27 The process of photosynthesis

Light energy, carbon dioxide and water are used by phototrophic organisms such as plants to make glucose and oxygen. This process is called photosynthesis.

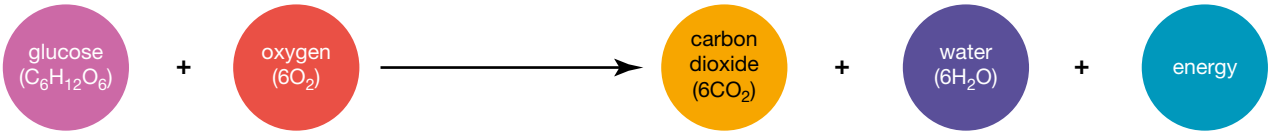

FIGURE 7.28 The process of cellular respiration

All living things use cellular respiration. During this process, glucose is converted into a form of energy that the cells can use. Carbon dioxide is one of the products of this reaction.

In terms of the carbon cycle, carbon dioxide is taken from the atmosphere during photosynthesis and released back into the atmosphere during cellular respiration. This suggests that, if producers are reduced in number or removed from ecosystems, less carbon dioxide will be removed from the atmosphere, resulting in an overall increase in this gas.

As well as this, often the land in which deforestation occurs is used for other purposes, such as urban and residential buildings or farming. Often, the replacements produce carbon dioxide (for example, cattle produce carbon dioxide by cellular respiration. This explains why cutting down trees and replacing them with buildings or crops with lower photosynthetic rates can contribute to the enhanced greenhouse effect, because more carbon dioxide is being released into the atmosphere.

Fossil fuels

Over millions of years and under extreme heat and pressure, once living animal and plant material was converted into fossil fuels like oil. This oil was then refined by humans to create fuels for cars as well as different types of plastics. Unfortunately, due to the rise in human population and reliance on various modes of transport to move people and products, the levels of carbon dioxide released through combustion has increased dramatically. The addition of more industrial buildings that burn fossils fuels has also added to this rise. This has resulted in an increase in Earth's average global temperature by over 1 °C since 1880, with two thirds of warming occurring since 1975!

Evidence

For thousands of years, snow has fallen in Antarctica. The snow turns to ice, which builds up over time. Dust, gases and other substances from the air became trapped in the ice. These trapped substances provide information about what was in the air at the time the snow fell. Scientists have used **ice cores** to track the air temperature and concentration of carbon dioxide near the Earth's surface in the past.

ice cores samples of ice extracted from ice sheets containing a build-up of dust, gases and other substances trapped over time

The graphs in figure 7.30 indicate the results of testing the ice core samples for carbon dioxide and air temperature.

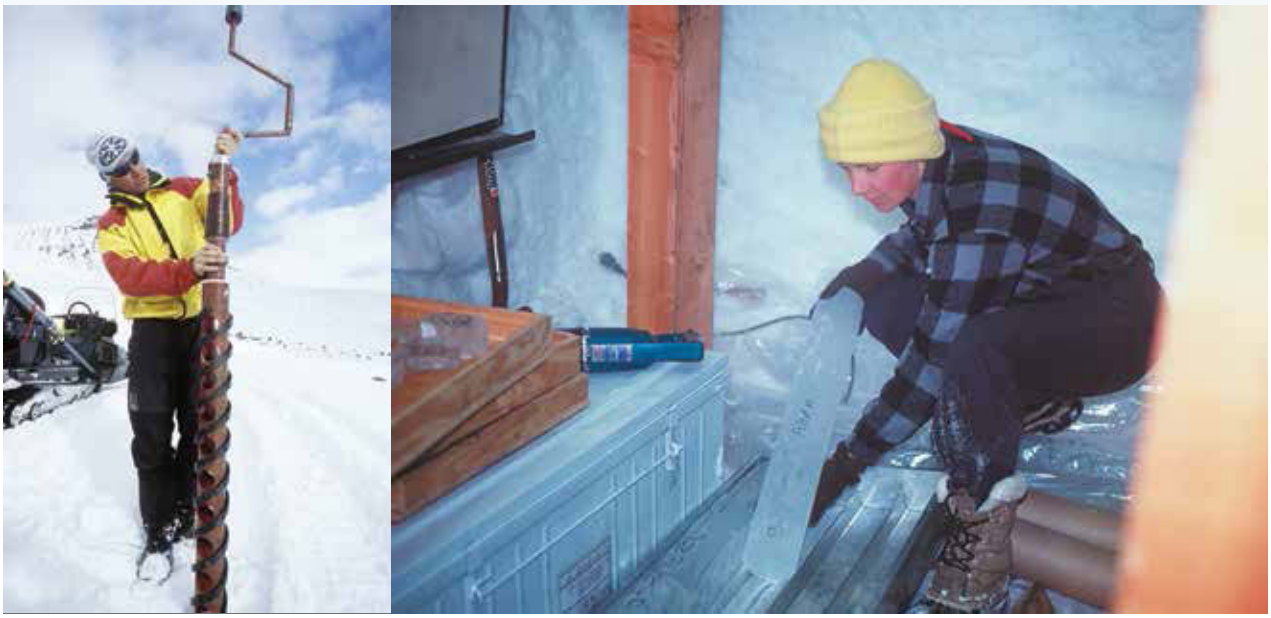

FIGURE 7.29 Ice cores drilled from more than 3.7 kilometres below the surface. Parts of the ice are more than 150 000 years old.

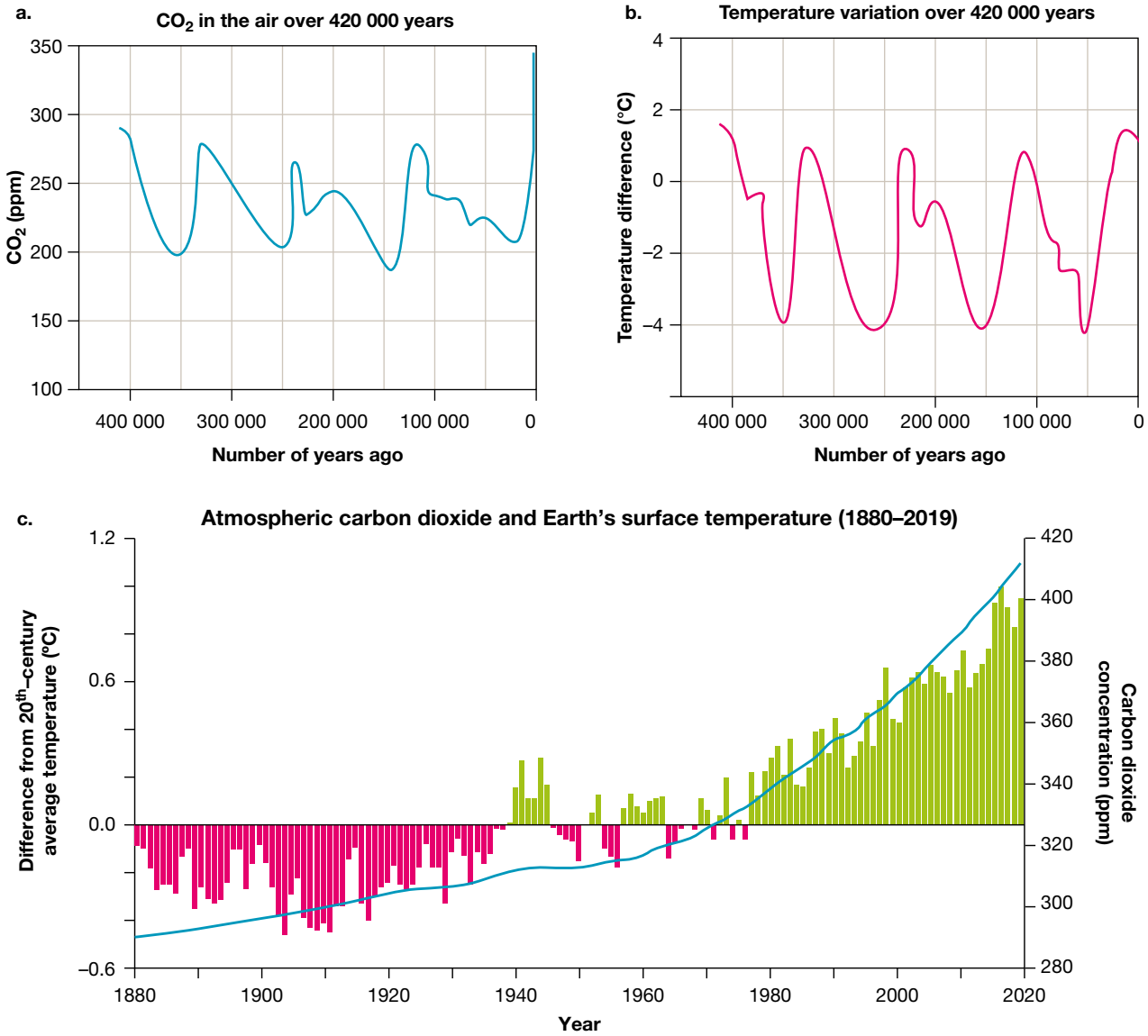

int-5885

FIGURE 7.30 **a.** Graphs of carbon dioxide concentration shown in parts per million (ppm) by volume, **b.** the temperature variation over the same time and **c.** a graph of Earth's surface temperature and atmospheric carbon dioxide 1880–2019.

Methane

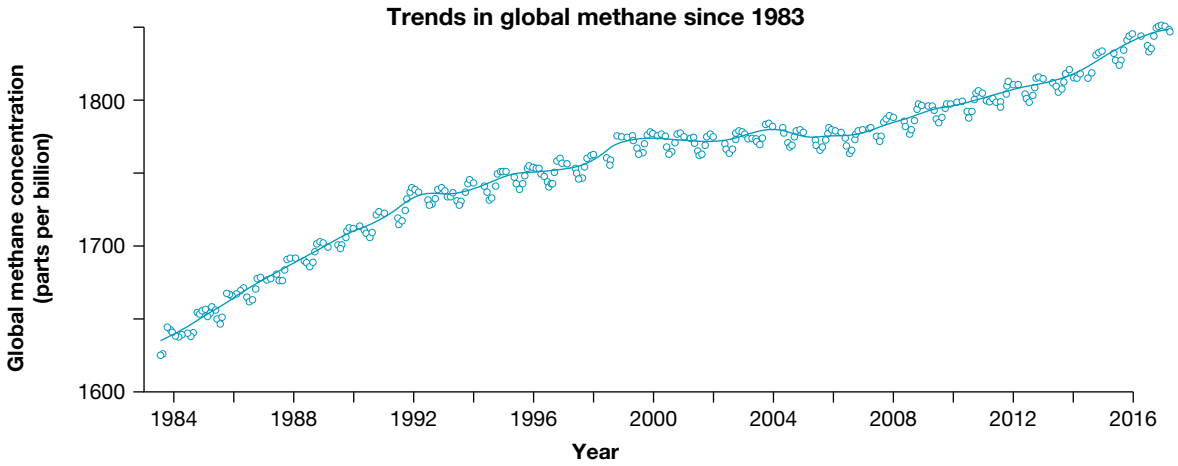

FIGURE 7.31 Trends in global methane since 1983 show methane levels are increasing.

While carbon dioxide has generally been the main focus of climate change research and action, methane also contributes to the enhanced greenhouse effect and accounts for about 20 per cent of the greenhouse gases produced. The amount of methane being produced has consistently risen in recent years, as shown in figure 7.31.

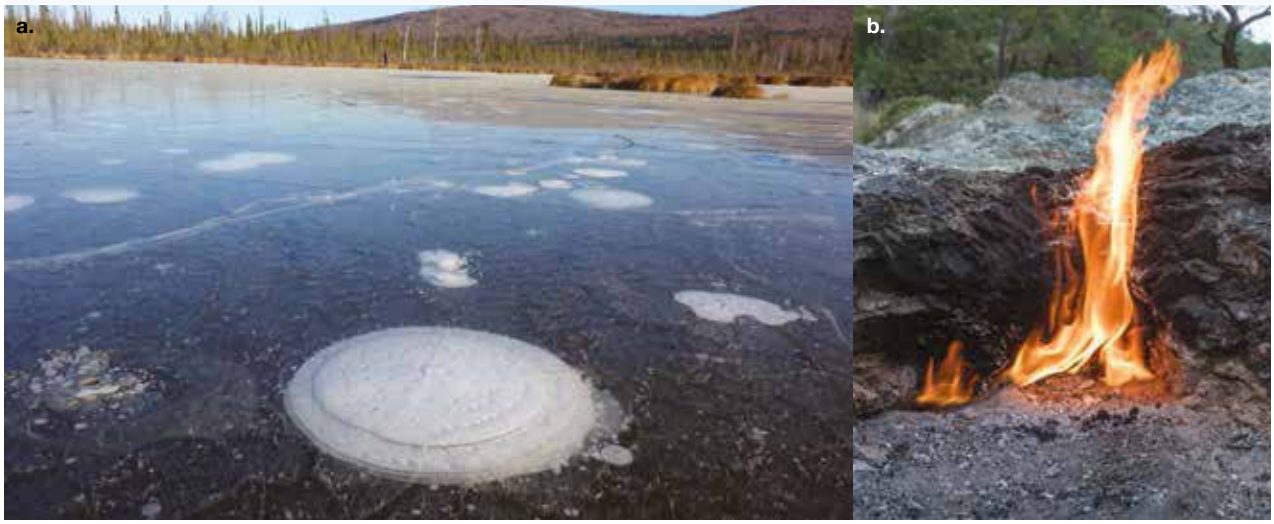

Methane (CH_4) is a natural gas that is colourless and odourless, and is produced through agriculture (cattle), wetlands, fossil fuel production and use, biomass burning and other natural emissions including melting **permafrost**, as shown in figure 7.32a. It is also highly flammable, as shown in figure 7.32b.

permafrost ground that is frozen for at least two continuous years

FIGURE 7.32 **a.** Methane bubbles in frozen lakes. As the Earth warms and the permafrost melts, this methane will be released into the atmosphere. **b.** Methane can easily flame when released into the atmosphere, as seen with the flames of burning methane on Mount Chimera, the largest abiogenic methane burning in the world.

Ozone

What's the problem with a hole in the sky?

About 90 per cent of the ozone in the atmosphere lies in the stratosphere, which extends from about 10 kilometres to 50 kilometres above the Earth's surface, where it blocks out more than 95 per cent of the ultraviolet (UV) rays entering the atmosphere.

During the 1980s, it was discovered that the amount of ozone (O_3) in the upper atmosphere was decreasing rapidly. The decline was so serious above the southern polar region that the term 'hole in the ozone layer' was used to describe it. Any decrease in the amount of ozone in the ozone layer is damaging to all living things because they are adapted to being protected from ultraviolet radiation by ozone. For humans, the damage can be in the form of sunburn and skin cancer.

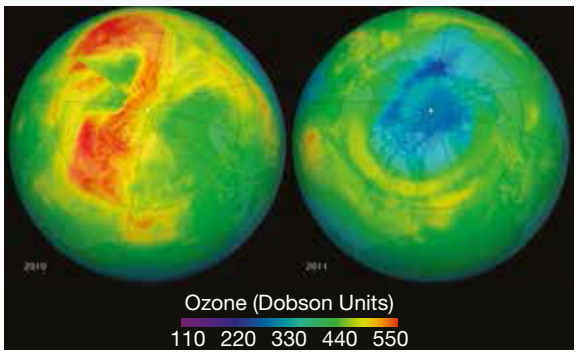

FIGURE 7.33 Ozone concentrations over the Arctic, 19 March 2010 (L) and 19 March 2011 (R). In 2010, a high concentration of ozone can be seen, compared to a low concentration in 2011.

ACTIVITY: Examining UV resistant material

Shine a UV light through UV resistant material. Add further layers of UV resistant material. What happens to the UV light when the thickness of the layers of UV resistant material changes?

What's the cause?

The main cause of the rapid depletion of ozone in the stratosphere is the emission of chlorine and bromine compounds, particularly chlorofluorocarbons (CFCs), which were once used widely in aerosol spray cans, refrigerators and air conditioners (refer back to figure 7.13 in section 7.2.3 on how CFCs break down ozone).

Not long after the discovery of the decrease in ozone, measurements taken by instruments in weather balloons and satellite images showed that the problem was far more serious than initially thought. As a result of international cooperation and recognition that the problem was urgent, the **Montreal Protocol** came into force in 1989, which involved the regulation and phase-out plan for CFCs.

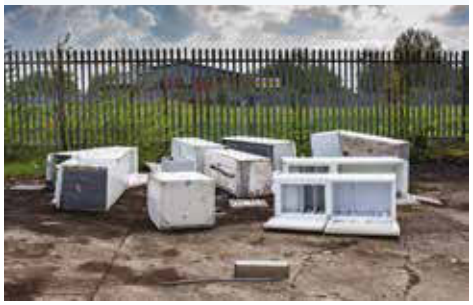

FIGURE 7.34 Ozone was depleted through the emission of CFCs, often used in old refrigerators.

Figure 7.35 shows an image from the Total Ozone Mapping Spectrometer (TOMS). These data are based on satellite observations that monitor global and regional trends in ozone and other tropospheric aerosols. The Dobson unit (DU) is a measure of total ozone. In the image, the darker reddish colours indicate a higher ozone concentration than the blue and purple colours. On the basis of the information shown in figure 7.35, how did Australia rate in terms of its total ozone measurement?

Montreal Protocol an international agreement with the goal of reducing and eliminating the use of substances such as CFCs that contribute to the depletion of the ozone layer

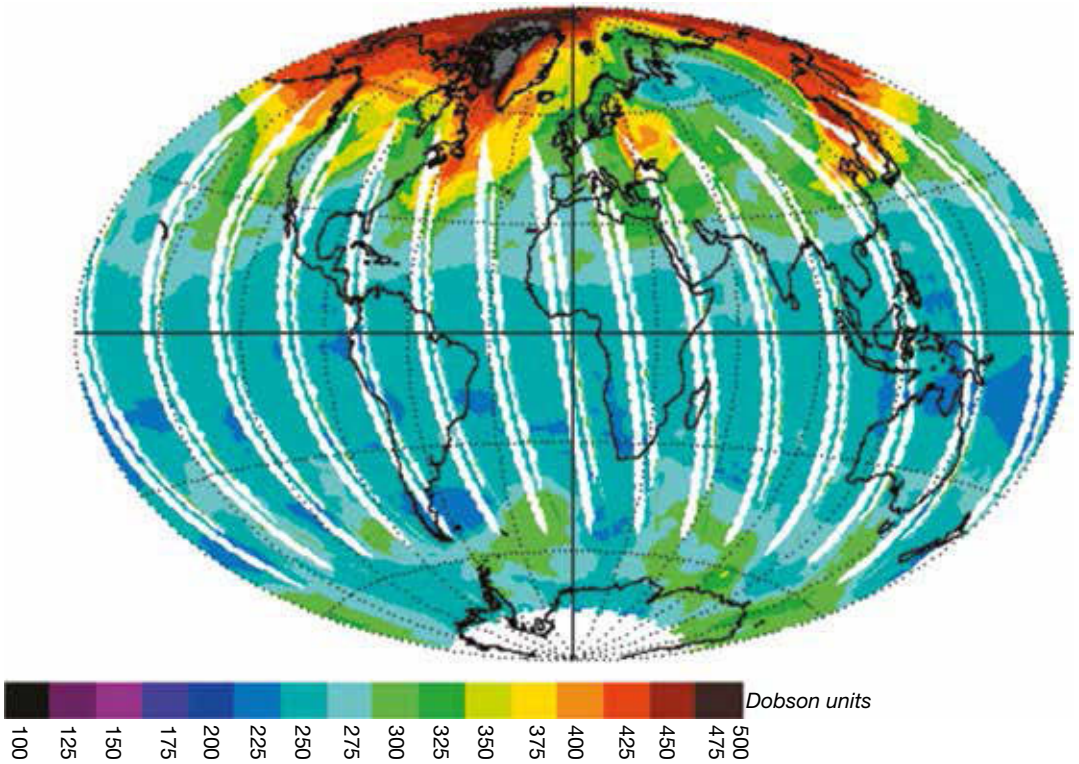

FIGURE 7.35 Total ozone levels measured on 10 April 2011

***Note*: measurements for Antarctica were not taken.**

In 2019, the ozone hole was the smallest recorded since 1982. It reached its peak of 16.4 million square kilometres in early September 2019, then shrank to less than 10 million square kilometres for the remainder of September and October.

DISCUSSION

Why do you think in 2019 the ozone hole was the smallest recorded since 1982? What do you expect will happen by the year 2050?

remote sensing data collection about Earth's biosphere completed from space by devices such as satellites

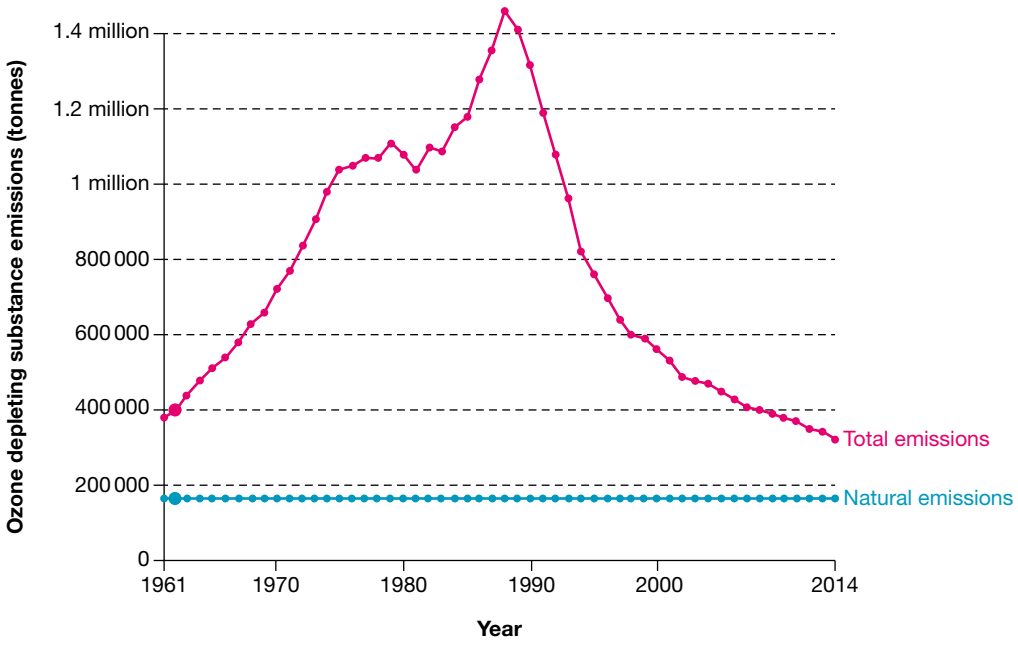

FIGURE 7.36 Ozone depleting substance emissions since 1961

SCIENCE AS A HUMAN ENDEAVOUR: Eyes in space

A number of other satellites are gathering data on Earth's biosphere from a distance. This type of data collection is called **remote sensing**. For example, the satellite *Terra* (shown schematically in figure 7.37) has a number of different instruments that gather different types of data on how Earth is changing in response to both natural changes and those caused by humans. This includes data of the land, oceans and atmosphere.

Scientists from different fields are also working together on collaborative projects that use data from remote-sensing observations to improve forecasting systems such as those that warn of future floods. They also explore sea surface temperature, using satellites and devices as shown in figure 7.38.

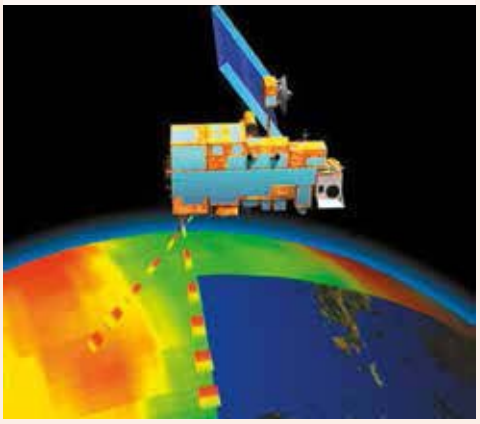

FIGURE 7.37 A diagram of *Terra*, the flagship satellite of the Earth Observing System

eles-2732

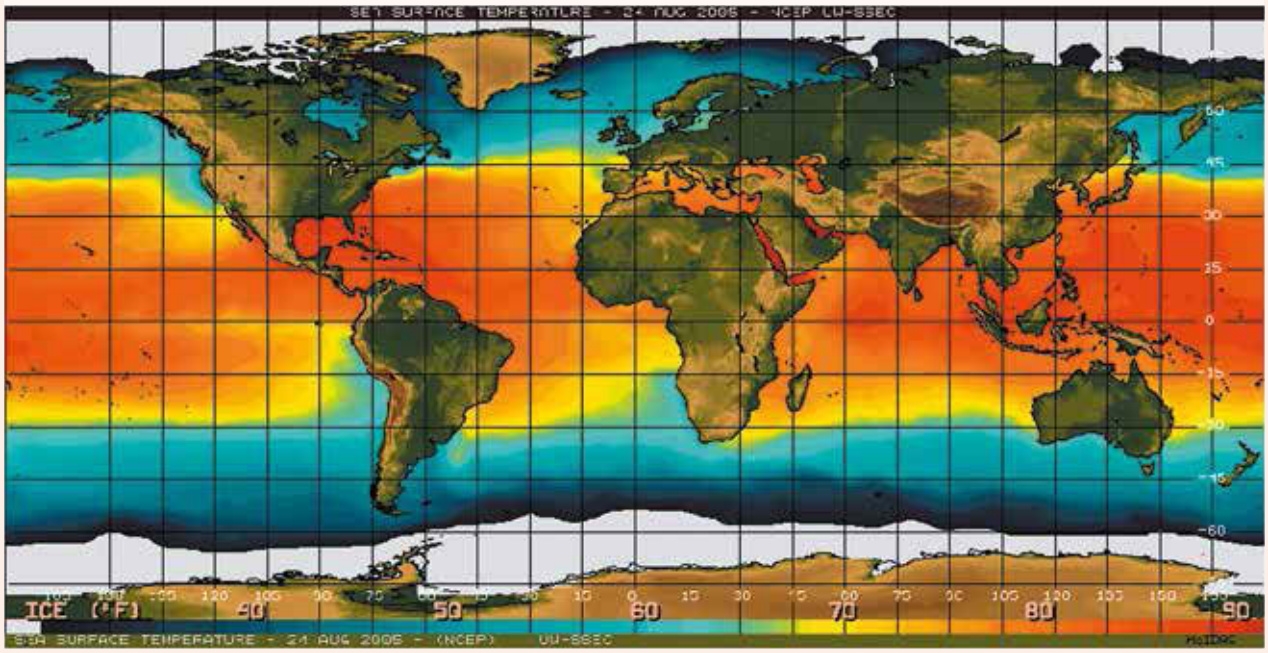

FIGURE 7.38 Colour-coded image of the sea surface temperature as revealed by an AVHRR (Advanced Very High Resolution Radiometer) carried on a satellite. Red represents the hottest and purple the coolest sea surface temperature.

DISCUSSION

1. Which of the following actions would you be prepared to take so that you can contribute to the fight against global warming?
   - Walk, cycle or use public transport rather than relying on someone to drive you to school, work or leisure activities.
   - Change your diet so that you eat less meat and more fruit and vegetables.
   - Recycle paper, aluminium and steel cans, glass and plastics.
   - Stop using electric clothes dryers and use outdoor clothes lines in dry weather and indoor folding clothes airers in wet weather to dry clothes.
   - Buy fewer clothes or buy clothes second-hand.
2. Select one of the actions in question 1 that the government could enforce by passing new laws, and explain how it could be done.

on Resources

eWorkbooks	Ozone layer (ewbk-4847) Secrets in the ice (ewbk-4849)
Video eLesson	Ozone is produced by smog (eles-2907)

7.4.2 Climate models

Meteorologists and other scientists use computer modelling to make predictions about climate change and the possible consequences. The computer programs used to model climate change simulate the circulation of air in the atmosphere and water in the oceans. An immense amount of data collected from the atmosphere, ocean and land surface is used, together with mathematical equations that describe the circulation. The laws of physics and chemistry, including the laws of conservation of energy and Newton's Laws of Motion, are an important part of the modelling process.

An example of this is looking at the change in global temperatures. It is predicted that by 2100, it could be 1.1 to 5.4 °C warmer than it is today!

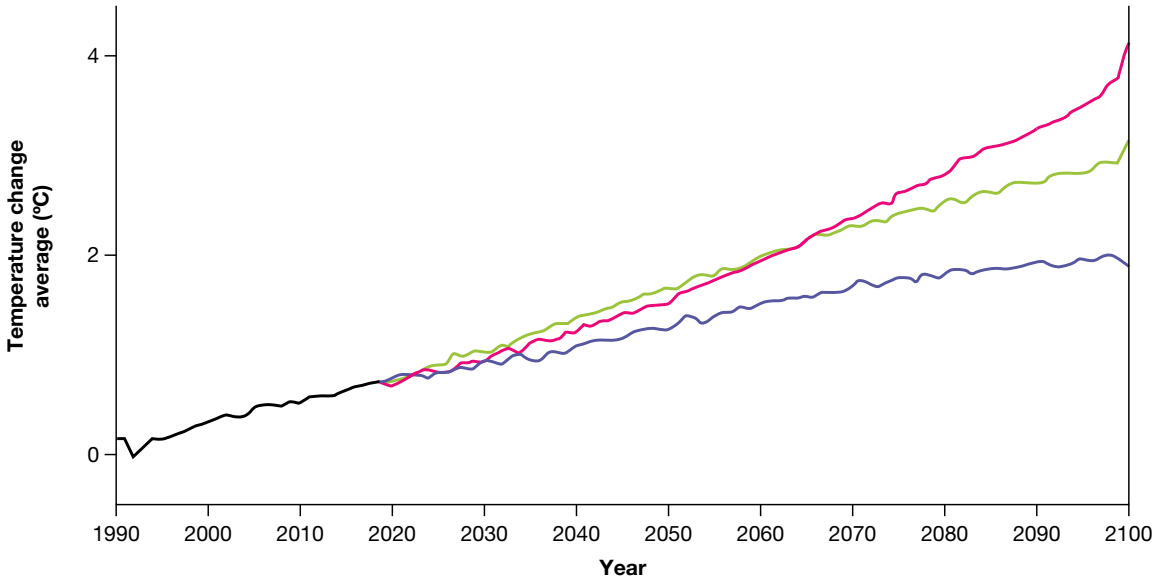

FIGURE 7.39 Earth's temperature change prediction in 2100. The black line represents an average of a set of temperatures. The coloured lines represent average expected temperatures under three emissions scenarios that may occur in the future. These scenarios are as follows. Humans worldwide make more sustainable choices and use renewable energy (purple), a balance is achieved between use of fossil fuels and renewable sources (green), and humans continue to accelerate carbon emissions (pink).

Although that increase doesn't sound like much, the consequences are very serious. Computer modelling suggests that the global temperature will not increase evenly across the continents. According to CSIRO, in Australia temperatures could increase by up to 2 ºC by 2030 and up to 6 ºC by 2070.

As a consequence, there will be:

- more hot days and fewer cold days
- an increase in rainfall in the north-east and a decrease in the south
- more bushfires
- more destructive tropical cyclones.

Paleoclimates

Paleoclimates offer a unique perspective in that they can show the wide range of climates over various time scales, and transitions between them. It is the study of Earth's climate using geological and biological evidence to reconstruct past climates around the world. This information can be used to develop climate models for future climate studies. Figure 7.40 shows examples of various paleoclimates throughout Earth's history.

paleoclimate the climate at a specific point geological history

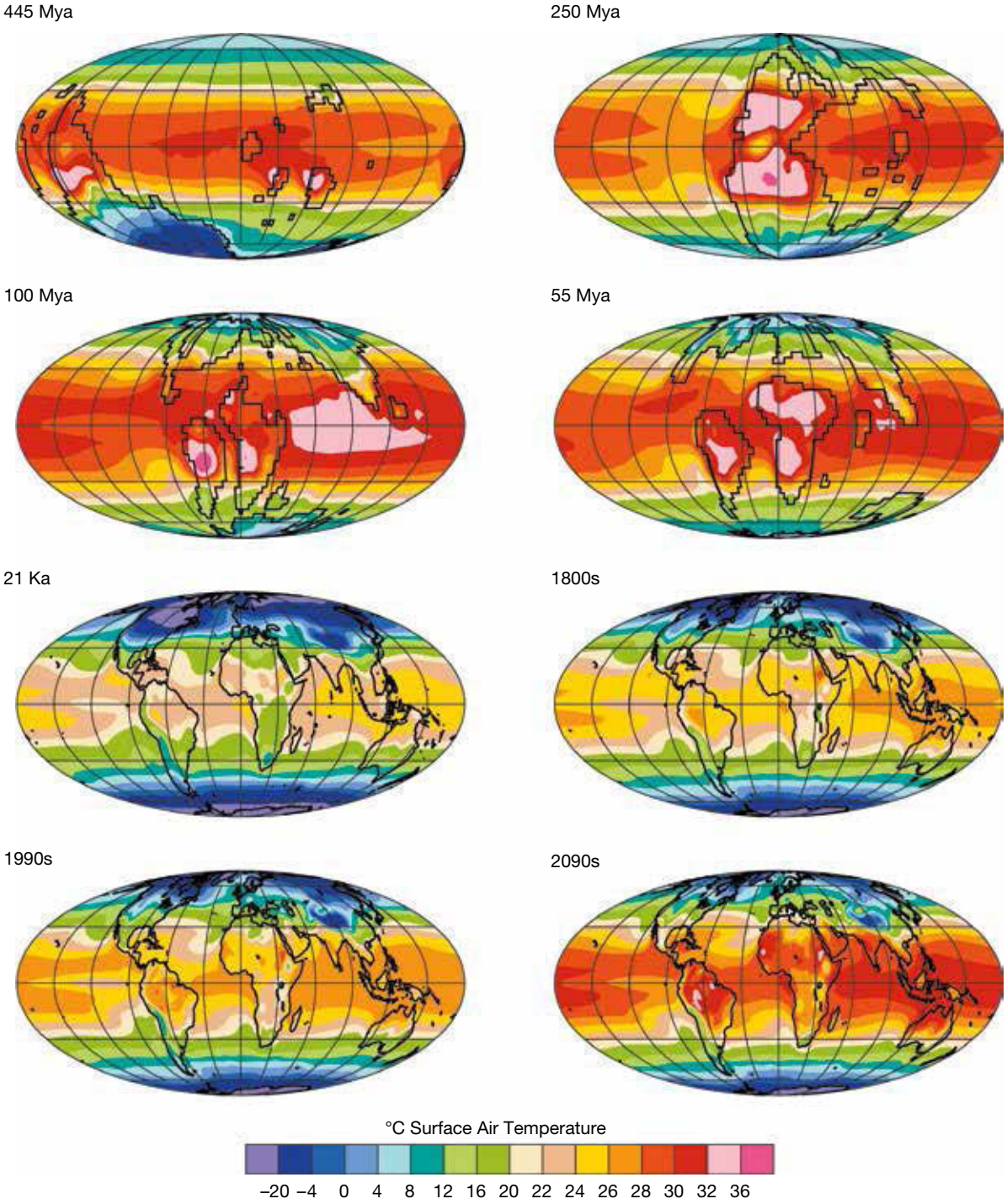

FIGURE 7.40 The study of paleoclimates throughout history may help us develop climate models to predict climates of the future. (Kya = thousand years ago; Mya = million years ago)

Scientists use proxies to help determine past climates. Proxies are biological, physical or chemical materials that are preserved as geological evidence. These are often preserved in paleoclimate archives, which can be gathered and analysed by scientists.

These studies include looking at ice cores, tree rings, sediments, coral and other climate archives. Figure 7.41 shows examples of evidence paleoclimate scientists gather.

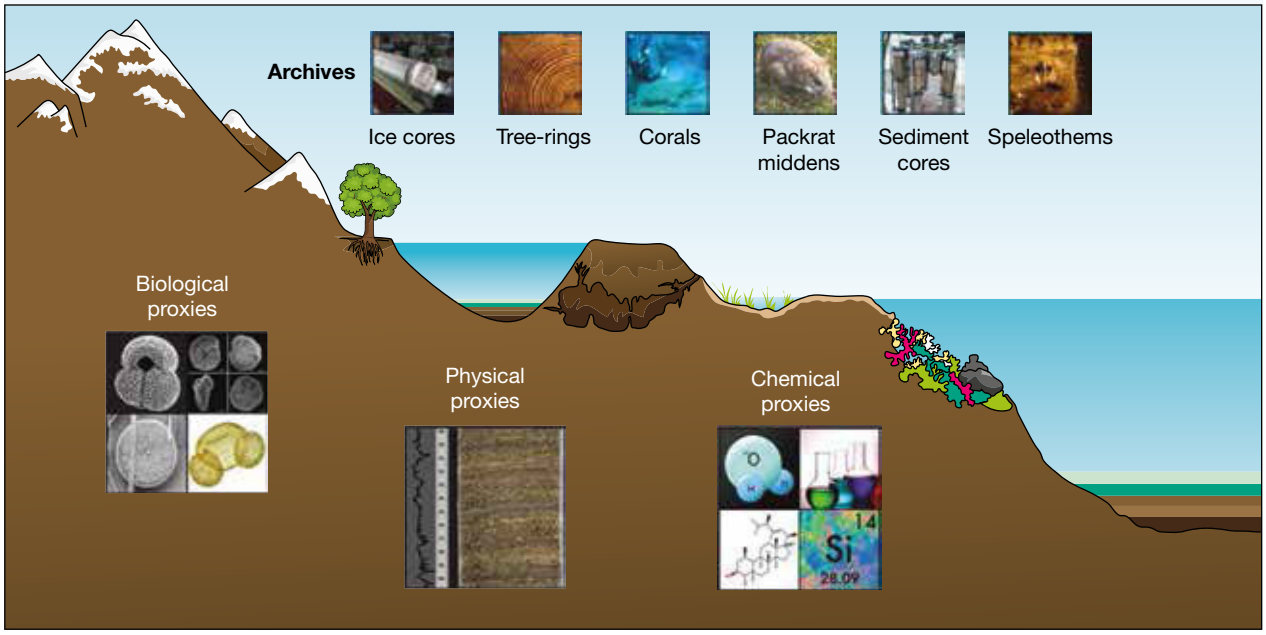

FIGURE 7.41 The kind of geological evidence paleoclimate scientists look for to help them determine what climates in the past were like

7.4.3 Global warming is a hot topic

As the physicist Niels Bohr reportedly said, 'Prediction is very difficult, especially of the future.'

While most scientists agree that an increase in the amount of carbon dioxide in the atmosphere is the main cause of global warming, they argue about the details of the cause and about the effects of global warming. The key arguments that scientists are involved in investigating and discussing can be divided into three categories:

1. Are humans responsible for global warming?
2. What will the effects of global warming be?
3. What can be done to stop global warming?

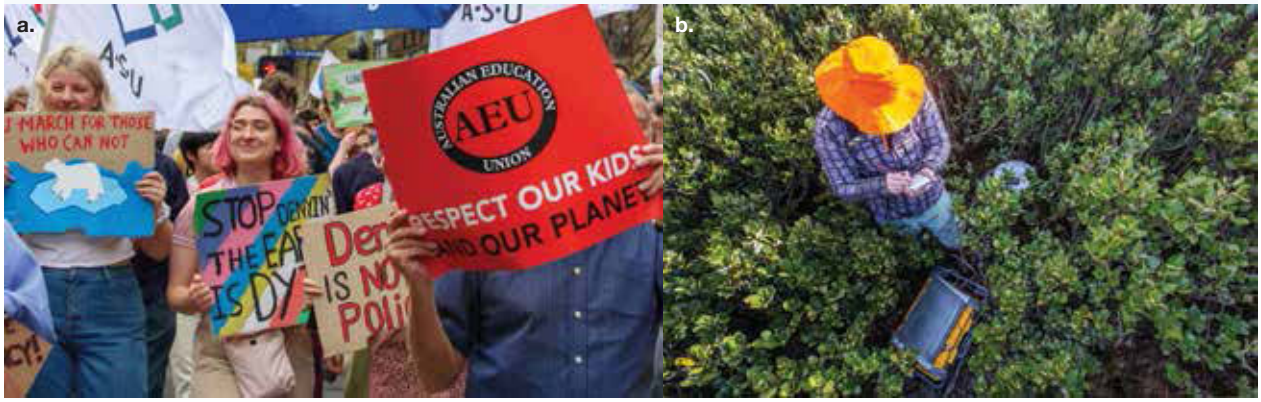

FIGURE 7.42 **a.** Climate protests in Melbourne in 2019 and **b.** a scientist measuring greenhouse gas emissions

SCIENCE AS A HUMAN ENDEAVOUR: Climate science in modern society

Climate science and policy

Global warming is a thorny problem, and clashes occur over climate science and policy. While some refer to this as the climate debate, to those deeply immersed in it, it may feel more like an ugly war. It has included frontline battles between science and opinion, politics, media and human psychology. There has been scepticism, outright denial, disrespect and even name-calling!

An Australian newspaper reported that, in one country, scientists trying to present evidence for human involvement in climate change were accused of holding elitist, arrogant views. The media has also reported that even in our own country some leading scientists have felt ignored and excluded from contributing to the development of key climate policies and discussions.

Global warming and climate change myths

Alternative ideas and myths about climate change have been developed. Climate change sceptics, for example, believe that humans are not to blame for rising global temperatures and that what is being experienced is merely part of a natural cycle.

Other common misconceptions, alternate ideas or myths around climate change include:

- Climates have changed before.
- It's cold outside so there can't be 'global warming'.
- There's no consensus the planet is actually warming.
- Carbon dioxide is not a pollutant.
- Climate scientists are conspiring to push 'global warming'.
- Climate models are unreliable.
- Changes are due to sunspots/galactic cosmic rays.
- Scientists manipulate all data tests to show a warming trend.

Climate science

Climate scientists are trying to find evidence against the hypothesis that global warming is caused mainly by humans releasing greenhouse gases into the atmosphere. That is, they are considering that the hypothesis may be wrong and are assessing other ways in which this warming may be occurring. Over the last 40 years, however, no evidence against the hypothesis has been found.

A difficulty for climate scientists is not just about predicting how the climate will change, but also in estimating the level of uncertainty within the prediction.

It is important to observe evidence over time — while trends across a year may seem insignificant, exploring the changes to the climate over a long period of time is much more powerful, and allows for trends and patterns around the changing climate to be more easily observed. As will be explored in subtopic 7.6, we are exploring many solutions that can help our changing climate.

on Resources

eWorkbook	Global warming and the greenhouse effect (ewbk-4851)
Video eLessons	Analysing core samples (eles-4176) Global warming in Australia (eles-0057)
Weblinks	2010 Sustainable Cities Index 2018 Sustainable Cities Index
assesson	Additional automatically marked question sets

7.4 Exercise

learnON

To answer questions online and to receive **immediate feedback** and **sample responses** for every question, go to your learnON title at www.jacplus.com.au.

Select your pathway

LEVEL 1	LEVEL 2	LEVEL 3
Questions 1, 3, 4, 5, 7	Questions 2, 6, 8, 10, 11	Questions 9, 12, 13, 14

Remember and understand

1. Match the following terms to their definition.

Term	Definition
a. The greenhouse effect	A. The maintenance of the Earth's temperatures by the atmospheric gases
b. The enhanced greenhouse effect	B. The rising temperature of the Earth
c. Global warming	C. Increase of greenhouse gases in the atmosphere that trap heat, causing the atmosphere to heat up

2. Identify each of the following statements as true or false. Explain your response for each.
   a. Earth's atmosphere consists of a blanket of gases that trap heat to keep the temperature of our planet stable.
   b. Cutting down trees and replacing them with buildings or crops with lower photosynthetic rates can contribute to the enhanced greenhouse effect.
   c. Scientists have used ice cores to track the air temperature and concentration of carbon dioxide near the Earth's surface in the past.
   d. Ozone (O_3) produced by photochemical reactions involving emissions from motor vehicles is a significant contributor to the enhanced greenhouse effect.
3. Suggest four consequences of global warming.
4. MC What is the greenhouse gas associated with sources such as rice paddies, livestock (for example, cows), bacteria in bogs and landfill?
   A. Carbon dioxide B. CFCs C. Methane D. Nitrous oxide
5. Identify the missing terms to complete the sentence, using the following terms:
   Terms: Carbon, cellular respiration, photosynthesis, taking up, release, fossil
   Within the _____ cycle, _____ involves the _____ of carbon dioxide from the atmosphere, whereas _____ and burning _____ fuels _____ carbon dioxide as a waste product into the atmosphere.

Apply and analyse

6. Describe the links between photosynthesis, cellular respiration, decomposition, fossil fuels and global warming.
7. Describe and provide examples showing why ozone in the Earth's stratosphere is important to humans and all other life on Earth.
8. Explain how scientists are able to determine the air temperature and the amount of carbon dioxide in the atmosphere hundreds of thousands of years ago when such measurements were not recorded.
9. Using a clear diagram, explain how the thawing of permafrost could increase the rate of global warming.
10. SIS Refer to the graph shown in figure 7.36.
    a. Based on the total emissions line shown, construct a graph showing the expected trend in the size of the ozone hole over this time period.
    b. Explain the expected observations if this graph were extended to 2020.

Evaluate and create

11. SIS Many people do not believe that climate change and global warming are taking place. Others acknowledge they are taking place but do not believe they are serious problems or they care caused by humans. Use the internet and other sources to list the arguments that these two groups of people use to support their beliefs and write an argumentative statement on your personal opinion on this topic.
12. SIS One of the difficulties of using models to predict future events such as carbon dioxide emissions is that scientists need to make assumptions about a series of possible future states based on known facts, rather than on accurate measurements of events from the past. This provides the opportunity for bias in selection. Find out more about the computer models used to predict these events and whether any bias may be present. Create a report to summarise your findings.
13. SIS
    a. What is TOMS and how does it get its data?
    b. What is a Dobson unit?
    c. Refer back to figure 7.35 and complete the following.
        i. Describe patterns of ozone coverage.
        ii. Interpret the patterns of ozone coverage.
        iii. State the Dobson unit range for Australia.
        iv. Interpret Australia's ozone pattern in terms of how effectively we may be protected against UV rays.
14. SIS Use the weblink for the **2010 Sustainable Cities Index** developed by the Australian Conservation Foundation (ACF). This index is based on a range of environmental, social and economic issues. It provides a snapshot of the performance of 20 of our largest cities and ranks them on their sustainability.
    a. Select the city closest to where you live. How did it rate in this index? Do you agree with the ACF's findings? Justify your response. Suggest ways in which your city's score could be improved.
    b. Select one of the criteria used and find out more about the method used to collect the data.
    c. Which of the 20 Australian cities scored as our most sustainable city? For which criterion did it score the highest? Suggest reasons for its high score.
    d. Which city scored the lowest? Suggest reasons for its low score and what it could do to improve this score.
    e. Use the weblink for the **2018 Sustainable Cities Index** to describe how Australian cities ranked globally in the different categories, and explain how this compares to the 2010 index.

Fully worked solutions and sample responses are available in your digital formats.

7.5 Biodiversity and climate change

LEARNING INTENTION

At the end of this subtopic you will be able to explain how sensitive climates are to small changes and describe how this can affect the biodiversity of living things and lead to extinction.

7.5.1 Climate sensitivity and biological implications

Will some parts of Earth get too hot for humans? Computer models are predicting that this could happen in some parts of the tropics in the future. Some scientists have suggested that under these hot and humid conditions, even someone standing in the shade in front of a fan could die of heat stress.

Changes in the Earth's climate due to global warming will probably affect the survival of living organisms. The survival of every living thing on Earth is dependent on the characteristics of its habitat, including some that will be affected by climate change. Some living things will be affected more than others.

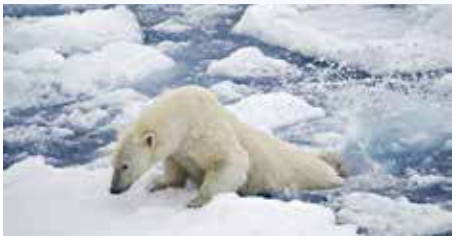

FIGURE 7.43 If the Earth's temperature increases, what will this mean for polar bears in the Arctic?

Climate sensitivity

How hot things get will depend on how much more carbon dioxide is pumped into the atmosphere and how much warming it produces. This is known as **climate sensitivity**. The Intergovernmental Panel on Climate Change (IPCC) suggests that temperatures may rise between 1.9 and 4.5 °C (around 3 °C) for every doubling of carbon dioxide concentration in the atmosphere. However, the IPCC's computer model is based only on fast feedback processes (see figure 7.44) and excludes slower processes such as the release of methane from thawing permafrost.

With a climate sensitivity of around 1.9 °C, it may take centuries for our planet to warm by 7 °C. With a climate sensitivity of around 4.5 °C, however, the increase could reach 7 °C within a century if we continue with our current levels of carbon dioxide production. The effects of increased temperature can be seen in figure 7.45.

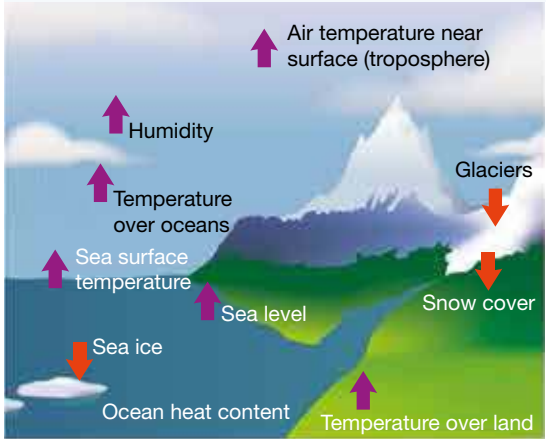

FIGURE 7.44 Increases and decreases are seen in various factors of our environment.

climate sensitivity the measure of temperature change in the climate, dependent on the amount of carbon dioxide released into the atmosphere

on Resources

Interactivity Changing climate indicators (int-5886)

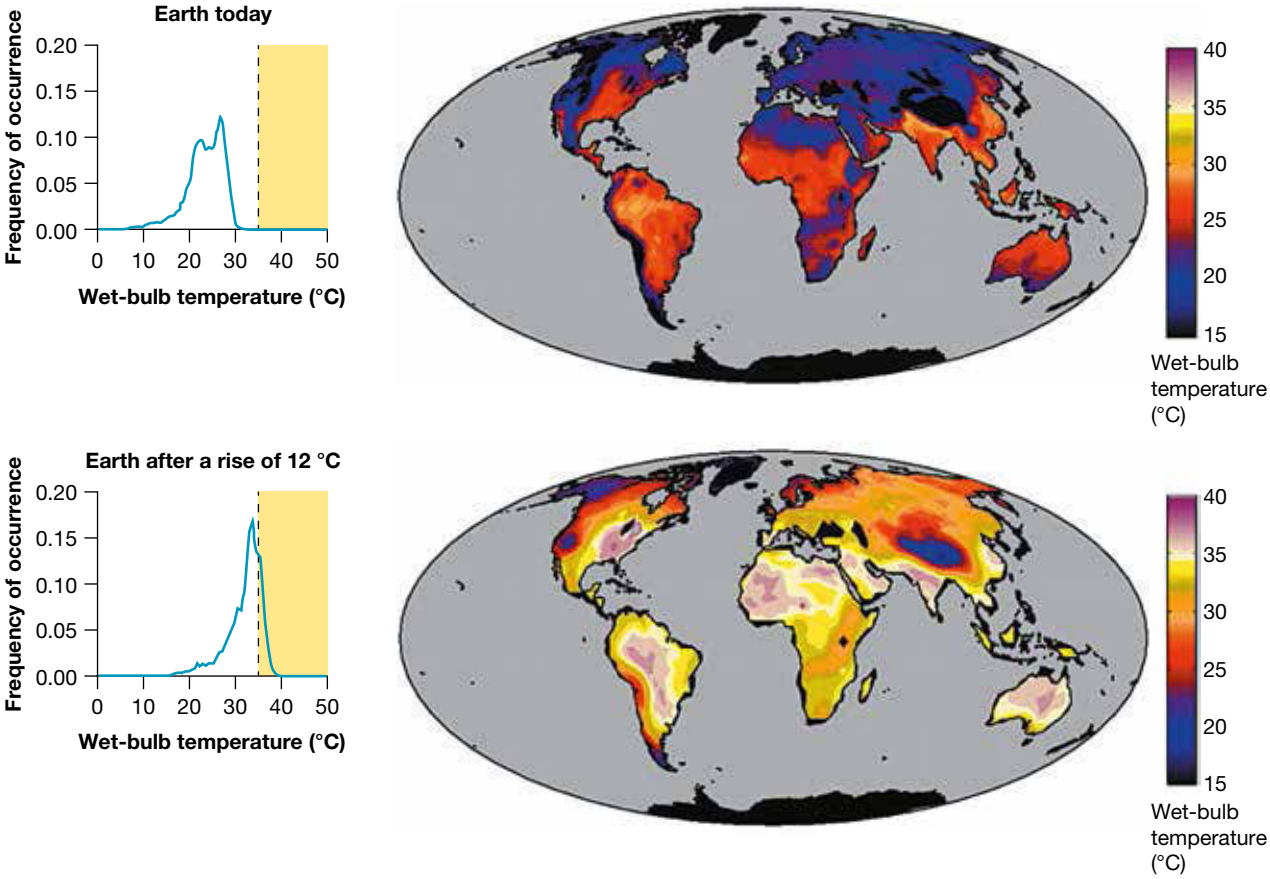

FIGURE 7.45 An increase in heat and humidity due to climate change could render half the world uninhabitable. In regions where the 'wet-bulb' temperature (the temperature to which objects can be cooled by evaporation) exceeds 35 °C (the human heat-stress limit), it would be impossible for people to survive without some kind of cooling system.

Will climate change shape human evolution?

Could Earth get too hot for humans? Does enough variation exist within our species so that if things do get too hot to handle, at least some of us will survive and our species will continue?

To function normally we need to maintain a core body temperature of around 37 °C. If this core temperature rises above 42 °C, we die (see figure 7.46).

Some researchers have used climate computer models to predict the impact of different levels of global warming on populations. Their data suggest that an increase of around 7 °C in the environment may result in heat and humidity that makes many locations on Earth intolerable. They suggest that at increased temperatures of 12 °C about half of the land inhabited today (including Australia) would be too hot to live in (refer to figure 7.45).

People living in the affected areas would need to wear 'cooling suits', live underground or stay in constantly air-conditioned environments. Organisms such as livestock or people who cannot afford these buffers may perish.

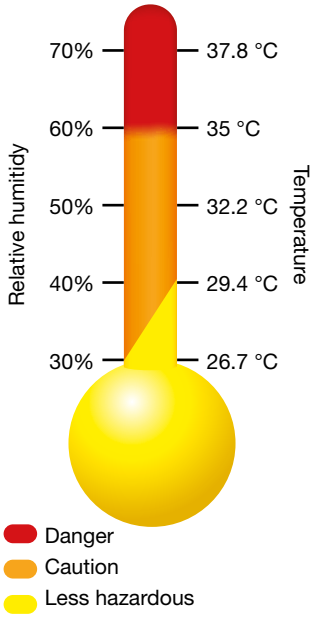

FIGURE 7.46 Relative humidity not only makes a hot day more unbearable, it can also make it more dangerous.

Adapting for the heat?

If Earth keeps warming up, over the long term will we see genetic shifts to select those variations with increased chances of survival? What will a human in a hot future world look like? Some evolutionary biologists have suggested slimmer and taller body shapes that radiate heat better, while at the same time carrying enough fat to be reproductively successful, would be selected for. Some palaeontologists, however, suggest that heat stress would be likely to drive the evolution of smaller mammals.

Dealing with disease

With warmer temperatures and global transport and global populations, scientists predict that humans may be more at risk of disease than at any other time in history. There may be an increased incidence of diseases such as food poisoning, skin cancers, eye cataracts and a new range of tropical diseases.

The presence of genes that provide quick resistance against the onslaught of future diseases is another factor that will determine who survives and who does not.

Are humans still evolving?

A hypothesis has suggested that global cooling was essential for the large brains of humans to evolve. If this hypothesis is supported, does this mean that global warming may lead to a reduction in the size of the human brain? Other scientists suggest that our modern brains have enabled us to develop culture and that as long as we have culture and technology, we will have a buffer against hot climates.

Research suggests that the human brain is still evolving. Scientists have identified two genes involved in regulating brain size that have been subject to recent natural selection (a mechanism of evolution).

on Resources

Video eLesson Polar bears (eles-2908)

7.5.2 The impact of biodiversity

When the first traces of life appeared on Earth about 3500 million years ago, the climate was hostile. Lightning bolts blasted through a warm atmosphere of hydrogen, methane, ammonia, water vapour and carbon dioxide. There was no oxygen until the first living organisms produced it through photosynthesis. Since then, the composition of gases in the Earth's atmosphere and its temperature have been constantly changing.

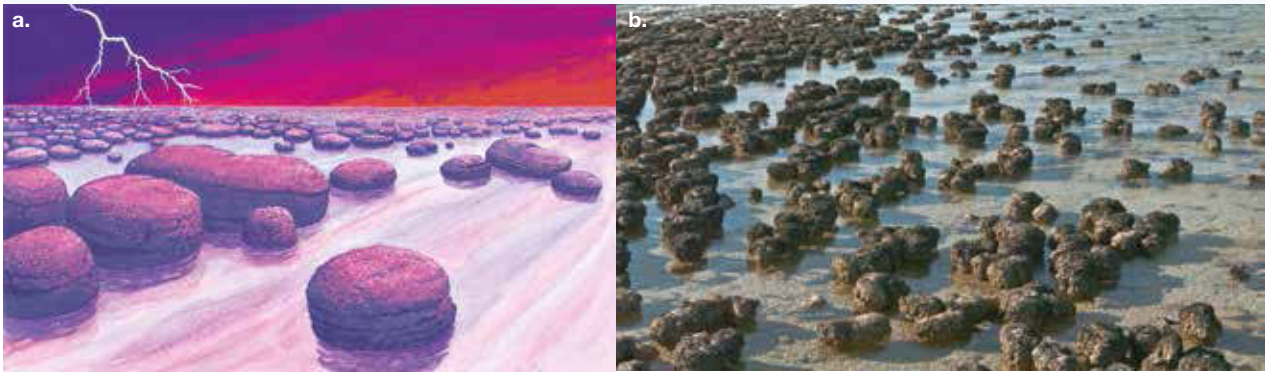

FIGURE 7.47 **a.** Earth was a hostile place 3500 million years ago. Fossils provide evidence of structures called stromatolites. They existed in warm sea water and consisted of cyanobacteria, one of the earliest forms of life. **b.** Stromatolites seen today in Shark Bay, Western Australia

Biodiversity

The evolution of life forms on Earth has occurred because some organisms are better suited to a particular environment than others. For some to be better suited than others, variation or diversity is needed.

In a global sense, biodiversity refers to the total variety of living things on Earth, their genes and the ecosystems in which they live. Biodiversity (or biological diversity) exists at the gene, species and ecosystem level.

Genetic diversity

Genetic diversity can be considered in terms of variation within the genes, which are made up of DNA. Individuals within a species share the same genes that code (with an environmental influence) for a particular feature or characteristic. However, alternative forms of these genes (alleles) can exist within the individuals.

Genetic variation is important for the long-term survival of a species because it increases the chance that at least one of the variations will enable some of the population to survive to reproduce the next generation (refer to topics 2 and 3, which explore genetics and evolution respectively).

Species diversity

Species diversity can be considered in terms of diversity in populations. While the combination of alleles (different forms of a gene) for a trait within an individual is called a genotype, the combination of all the alleles within a group of individuals of the same species living in a particular place at a particular time (population) is called a **gene pool**.

All environments change over time. It is the diversity (or variation) of the alleles within the gene pool that contributes to the number of possible combinations that could be used to produce the next generation. Increased variety in the expression of these alleles as phenotypes (traits) of the offspring means an increased chance that some of these offspring will be able to survive in the environment in which they are born and will live — even if that environment changes.

If little variation exists in the gene pool, there is less chance of the offspring being able to survive possible changes in their environment such as climate and the availability of habitat, food, mates or other resources. The consequences of this limited diversity within the population may lead to the **extinction** of the species.

gene pool the total genetic information of a population, usually expressed in terms of allele frequency

extinction complete loss of a species when the last organism of the species dies

In Australia, an example of an animal with low genetic diversity is the Tasmanian devil. Due to a low population (either through hunting or weather events), more inbreeding occurred. This has made them more susceptible to diseases — in particular, the devil facial tumour disease (DFTD), as seen in figure 7.48. With at least 80 per cent of the wild population suffering from DFTD, will the Tasmanian devil survive if the climate changes?

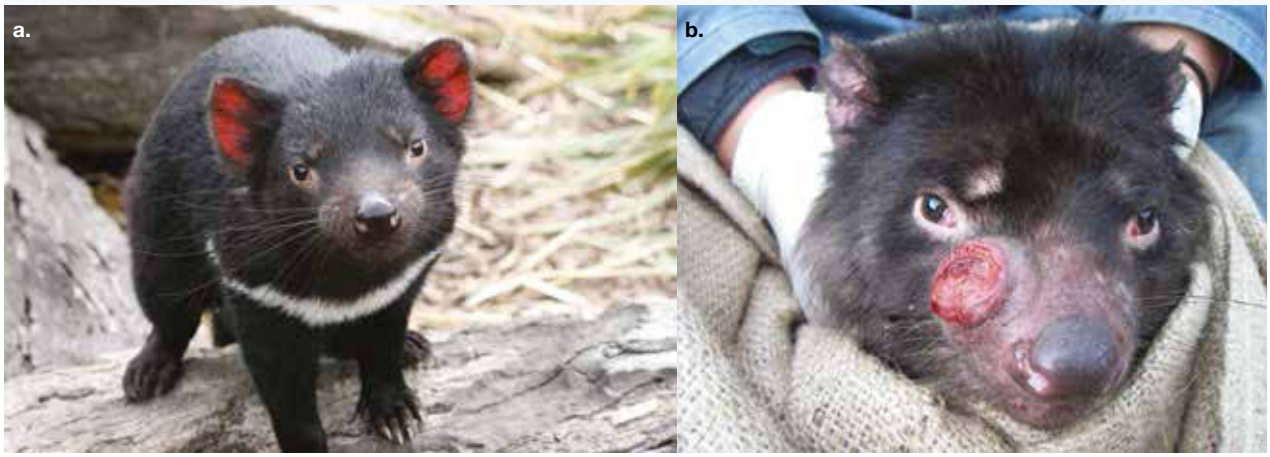

FIGURE 7.48 **a.** The unique Tasmanian devil and **b.** the disease currently ravaging their population

BACKGROUND KNOWLEDGE: Passing genes on to the next generation

Genes code for proteins, which lead to a great number of different phenotypes or traits. We can predict how these genes are inherited.

Let's explore this with peppered moths, which can be black or white. This affects its ability to survive in certain conditions.

The allele (variation of a gene) for moth colour can be assigned as follows:

- B — black
- b — white.

If a black moth with the genotype Bb breeds with a white moth with genotype bb, we can predict the resulting offspring using a Punnett square, as shown in table 7.2. (Refer to topic 2 for information about Punnett squares.)

This shows a 50 per cent chance that their offspring will be black and a 50 per cent chance their offspring will be white.

Sexual reproduction allows for an increase in genetic diversity within a species.

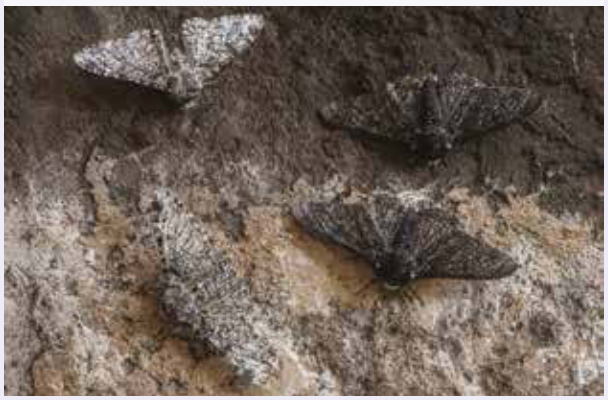

FIGURE 7.49 Genetic variation in moths leads to different colours. The colour of the moth helps with their ability to camouflage and escape predators.

TABLE 7.2 A Punnett square.

	B	b
b	Bb	bb
b	Bb	bb

DISCUSSION

The sex of turtles is affected by the temperature. Above 29 °C, mainly females are produced, while below 29 °C, more males are produced. Turtle eggs develop successfullly in a temperature range of 25 to 35 °C. If the Earth gets too warm or too cold in certain areas, what effect will this have on turtle populations?

Ecological diversity

Ecological diversity can be considered in terms of the diversity in ecosystems. The extinction of a particular species within an ecosystem may affect the survival of other species within that ecosystem. The extinct species' disappearance will have consequences for the food supplies of others within its food web. Unless other species can take its place without having a negative effect on others, the survival of other species may be threatened.

Increased biodiversity within ecosystems can reduce the consequences of losing a species to which the survival of others is linked. Likewise, reduced biodiversity in these ecosystems can lead to the extinction of other species.

In the early 1900s in Yellowstone National Park in the United States, wolves were eliminated because the park did not provide protection for predators and they were hunted through government-approved predator control programs. Removing this apex predator from this ecosystem, however, resulted in major changes in the park, as shown in table 7.3. The reintroduction of wolves to Yellowstone National Park enabled the ecosystem to be rebalanced.

TABLE 7.3 Ecosystems are sensitive to changes. A balancing act is required to ensure the survival of species.

Pre-1995	Post-1995 after wolves re-introduced
Elk populations increased because their main predator was no longer around.	Elk populations decreased due to the presence of the wolves (their main predator), and due to changes in their behaviour because the re-introduction pushed elk into less favourable habitats, raised their stress levels and lowered their overall birth rate.
Coyote populations increased as well since wolves are their predators.	Coyote populations decreased dramatically; after about two years of the re-introduction of wolves, coyote populations had reduced by 50 per cent.
Local flora died because of overgrazing by the elk, including the aspen and cottonwool.	Flora and fauna were able to recover beause the elk now had to spread themselves out. This lead to an increase of berries, which benefitted the grizzly bear population.
No known beaver populations inhabited the park.	By 2011, nine beaver colonies had been formed. Because the elk now had to cover more land, they were not destroying the willow plant, which the beavers needed to survive the winter. Beaver dams help counter erosion, provide shaded water for fish and habitats for a variety of mammals.
Cougars and coyote took over territories once belonging to the wolves.	Cougars and coyotes returned to their more traditional mountainside territory.

Mass extinctions

As outlined in section 7.1.3, many scientists believe that we are currently experiencing the sixth mass extinction. Five other mass extinctions have occurred as a result of global climate change.

Those with the view that humans are to blame divide this sixth extinction into two phases. The first phase began about 100 000 years ago when the first modern humans began to spread throughout the world. The second phase began when humans started to use agriculture around 10 000 years ago.

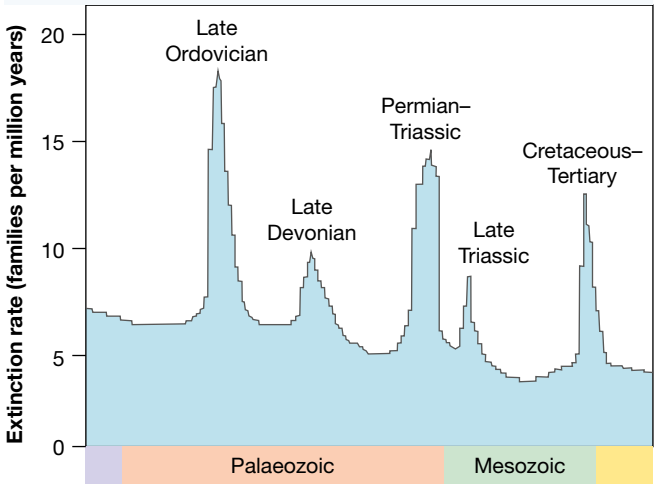

FIGURE 7.50 Five mass extinctions in the past

DISCUSSION

A 2008 study has shown that as human population has increased, so has the extinction of flora and fauna. This is shown in the graph in figure 7.51.

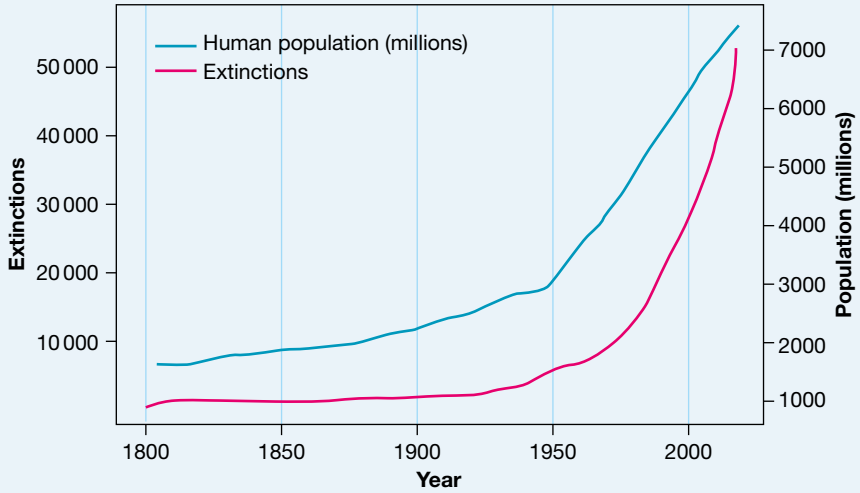

FIGURE 7.51 Data relating to humans and species extinction

Data source: Scott, J.M. 2008. *Threats to Biological Diversity;* Global, Continental, Local. U.S. Geological Survey, Idaho Cooperative Fish and Wildlife, Research Unit, University Of Idaho.

Based on this data, do you think humans are the cause of a sixth main extinction event? What do you think the future might look like for animals and what might we need to do to combat this?

The extinction of amphibians

Since 1980, more than 150 species of amphibians have become extinct. This compares poorly with background extinctions of 1 every 250 years. Depletion of the ozone layer has been revived as an explanation for the extinction of amphibians after the discovery that increased ultraviolet-b radiation makes striped marsh frog tadpoles more vulnerable to predators.

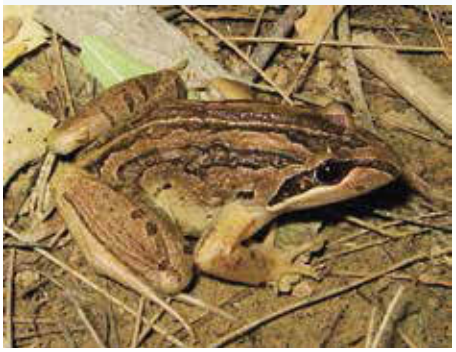

FIGURE 7.52 Many amphibian species have become extinct.

on Resources

Weblinks Ongoing loss of biodiversity in amphibians

Risk of extinction to amphibians

7.5.3 Impact on oceans

Some marine life will suffer and could even become extinct because of changes in water temperature. Changing temperatures and ocean currents could separate some marine species from their food source. Some marine animals depend on microscopic plankton that float along with the currents. Others depend on species from warmer or colder layers of water than the layer in which they live. It is also possible that some species will suffer from the reduction of oxygen dissolved in ocean water because of increases in temperature. The habitats of some species could be destroyed by rising sea levels.

Rising sea levels are likely to cause the flooding of low-lying islands and coastal regions, such as those shown in figure 7.53.

FIGURE 7.53 **a.** The low-lying Pacific nation of Kiribati is planning to relocate its population because of the threat of rising sea levels. **b.** Significant changes in distribution of about 30 per cent of coastal fish species in south-east Australia are being blamed on climate change.

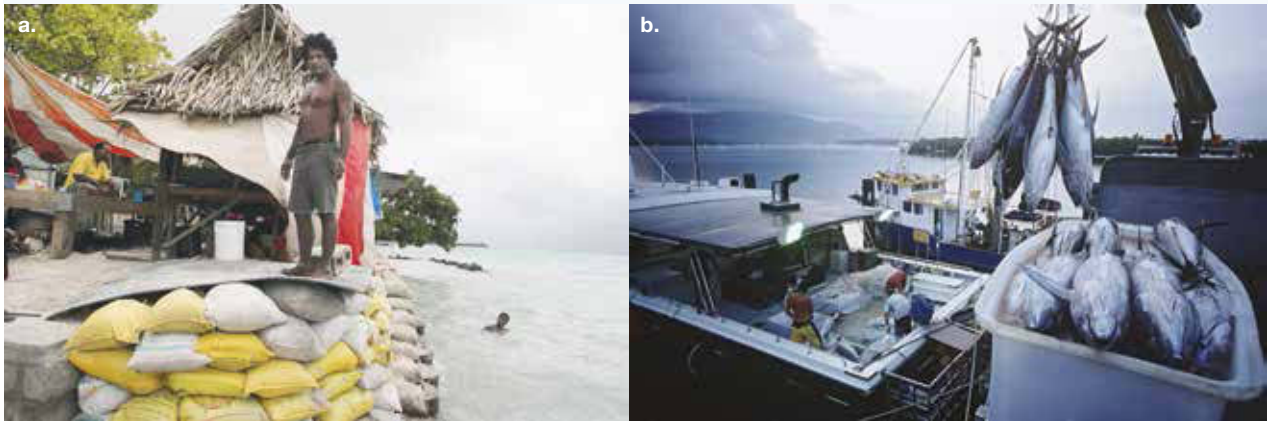

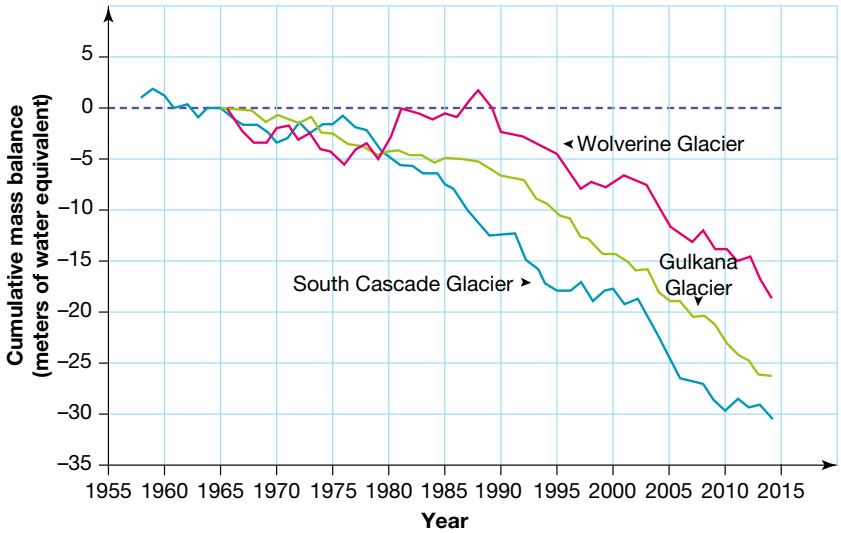

FIGURE 7.54 The change in mass of glaciers found in the US show a disturbing decrease in their size.

According to tide-gauge records, the average global sea level has increased by between 10 cm and 20 cm during the past 100 years (see figure 7.55). Sea levels are expected to rise further due to:

- the warming ocean water and its resulting thermal expansion
- the melting of glaciers, the polar ice caps and the ice sheets of Greenland and Antarctica. According to NASA, sea ice in the Arctic is melting at the rate of 9 per cent every ten years. Of the world's 88 glaciers, 84 are receding due to melting ice.

Scientists from both the CSIRO Climate Adaptation Flagship and the Wealth from Oceans Flagship have identified shifts in the distribution of 43 coastal fish species in south-east Australia, likely due to these changing sea levels.

FIGURE 7.55 Projected sea level rise for a scenario where the greenhouse emission rate is high but is stabilised by 2100 using a range of technologies and strategies to reduce the emission rate

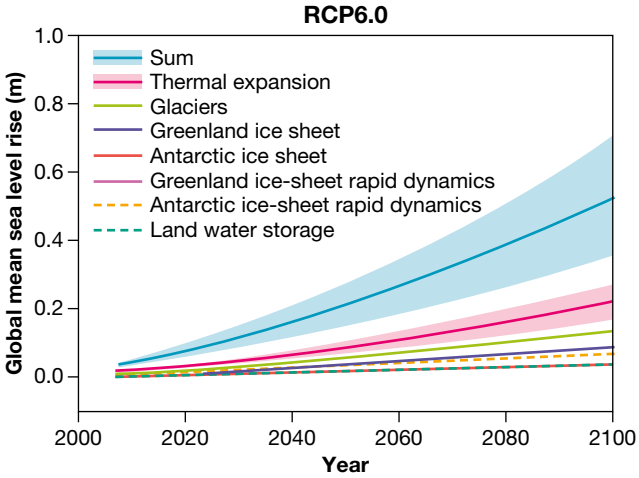

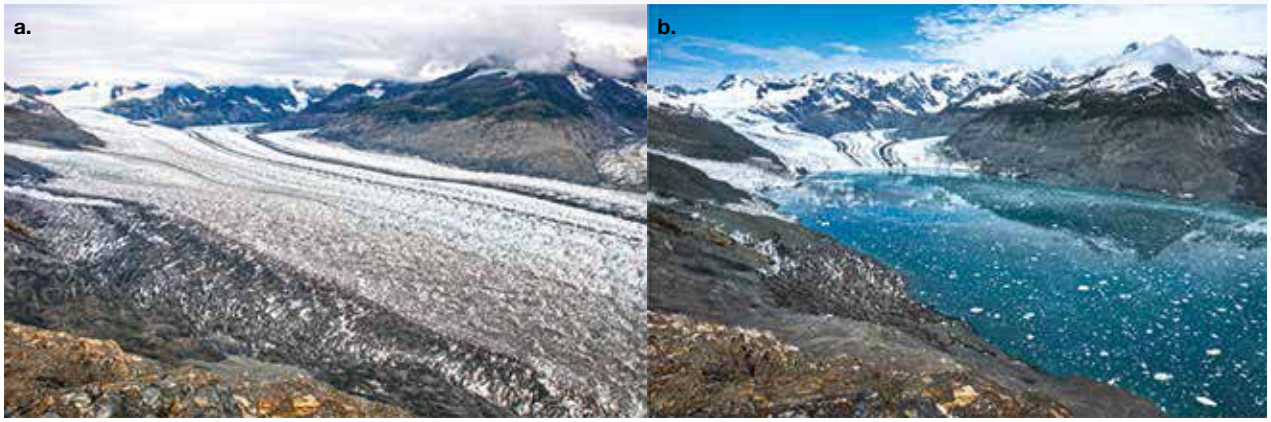

FIGURE 7.56 Photos taken of the Columbia Glacier, Alaska, in **a.** 2009 and **b.** 2015

elog-0574

INVESTIGATION 7.4

Investigating rising ocean levels

Aim

To model how temperature affects how ocean levels rise

Materials

- a tray of ice cubes (around 20 ice cubes)
- 5 × 250 mL beakers (larger sizes may be used, but it can be more difficult to see height change)
- water
- water baths set to varying temperatures
- ruler
- timer

Method

1. Write a hypothesis for your investigation before you commence.
2. Fill each beaker with 100 mL of water. Ensure the beakers are all the same shape so 100 mL is the same height.
3. Add 4 ice cubes in each beaker and record the water level.
4. Place each beaker in a water bath of varying temperatures (20 °C, 25 °C, 30 °C, 35 °C). Leave one at room temperature, ensuring you record the temperature.
5. Start a timer and start timing for 5 minutes.
6. After 5 minutes, measure the height of the water level in each beaker.
7. If all the ice hasn't melted yet, place each beaker in the water baths for another 5 minutes and repeat the measurement.

Results

Complete the following results table. You should add an appropriate heading for your table.

TABLE Changes in water levels at different temperatures

Beaker	Temperature of water bath	Initial water height (cm)	Final water height (cm)	Change in water level (cm)
1				
2				
3				
4				
5				

Discussion

1. Identify all the variables in this investigation, and determine if they are independent, dependent or controlled.
2. Why was it important to use beakers of the same size and shape?
3. How does temperature affect water levels?
4. What does this suggest about ocean levels if the temperature continues to rise globally?
5. How might this impact biodiversity and the survival of species?

Conclusion

Write a conclusion for your investigation that links back to your aim and hypothesis.

on Resources

eWorkbook How climate change impacts biodiversity (ewbk-4853)

assesson Additional automatically marked question sets

7.5 Exercise

learnon

To answer questions online and to receive **immediate feedback** and **sample responses** for every question, go to your learnON title at www.jacplus.com.au.

Select your pathway

LEVEL 1	LEVEL 2	LEVEL 3
Questions	Questions	Questions
1, 2, 4, 6	3, 7, 8, 10	5, 9, 11, 12, 13

Remember and understand

1. Match the type of diversity with its most appropriate description.

Term	Description
a. Biodiversity	A. Diversity in ecosystems
b. Genetic diversity	B. Total variety of living things on Earth, their genes and the ecosystem in which they live
c. Species diversity	C. Diversity in populations of organisms
d. Ecosystem diversity	D. Variation within genes (alleles), which are made up of DNA

2. a. State the core body temperature that humans need to maintain.
   b. Describe what happens if the core body temperature of a human rises above 42 °C.
3. Suggest strategies that people living in areas affected by extreme heat and humidity might use to survive.
4. What is meant by the term *climate sensitivity*?
5. Identify the missing words to complete the sentence.
   Genetic variation is important for the long-term survival of a species because it _____ the chance that at least one of the variations will enable _____ of the population to survive to _____ the trait on to the next generation.

Apply and analyse

6. Suggest a connection between global warming and changed abiotic factors (non-living) within ecosystems.
7. Select a land-based living organism. Outline the likely effect on this organism caused by the following.
   a. Rising sea levels
   b. An increase in average temperatures

8. Do living organisms always have a negative effect on their environment? Justify your response and include a supporting example.
9. Suggest different ways in which Australia's biodiversity has changed due to climate change, providing at least two supporting examples.

Evaluate and create

10. While the yields of some types of crops, such as wheat and rice, may increase in conditions with higher carbon dioxide concentrations, increases in temperatures may be detrimental to other types of crops. Research and create a visual summary of the effects of global warming on at least three different types of crops.
11. Some palaeontologists suggest that mammals get smaller as the climate gets warmer. Investigate this hypothesis and record your evidence for or against it with current examples.
12. SIS The biggest problem connected to the effects of climate in Kakadu's coastal floodplain is the rise in sea level. Salt water has already intruded in various parts of the park and has affected the local populations of *Melaleuca* (paperbark) trees and magpie geese. Research and create a report on the current and possible effects of rising sea levels in Kakadu.
13. SIS
    a.

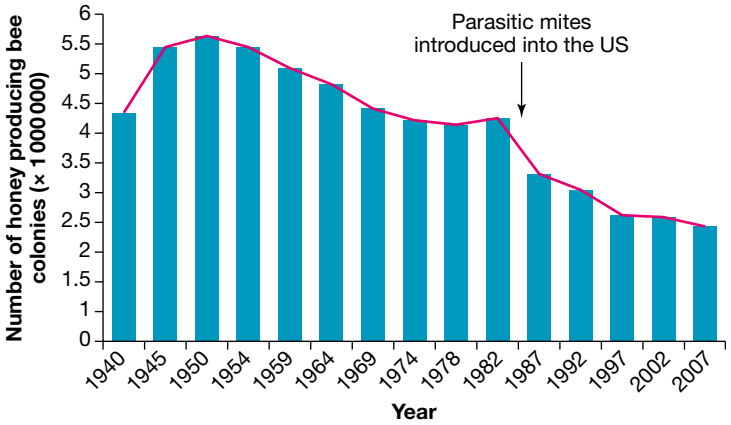

Looking at the graph provided, describe any trends in the data and conclude what is happening to the number of honey producing bee colonies.
    b. Why are people concerned about this decline? What factors are contributing to lower populations around the world?
    c. How are bees (and insects) an important part of any ecosystem?
    d. What is the cost to countries if bee numbers continue to decline?
    e. How is activism helping save the bee populations?
    f. Should governments be doing more to protect insects? Is any legislation in place to protect them?

The change in honey producing bees between 1940 and 2007

Data source: US Department of Agriculture's (USDA) National Agricultural Statistics Service (NASS)

Fully worked solutions and sample responses are available in your digital formats.

7.6 Cool solutions

LEARNING INTENTION

At the end of this subtopic you will be able to describe the various solutions being investigated to help reduce carbon and greenhouse gas emissions, and explain how countries are working together on these solutions.

7.6.1 Finding solutions

While climate change may seem daunting, we are in an incredibly powerful position to instigate change. What can we do to fix the climate change and global warming problem?

No-one can be certain about the actual consequences of climate change. So many variables influence climate that computer modelling cannot provide completely accurate predictions. However, plenty of evidence indicates that the levels of the greenhouse gases carbon dioxide, methane and nitrous oxide have been increasing over the past 100 years and will continue to increase.

It is clear that global warming must be slowed by reducing the emission of greenhouse gases. This is no easy task and requires:

- a significant reduction in our use of fossil fuels. This requires not only a reduction in our use of electricity, natural gas and motor fuels, but also an increase in our use of alternative energy sources such as wind, solar and wave energy.
- the development of more energy-efficient devices to ensure that less energy is wasted, and a change in our consumption of food to reduce our dependence on livestock that release methane and nitrous oxide into the atmosphere. We may have to eat less meat and more locally grown fruit and vegetables.
- the recycling of products such as glass, paper, metals and plastic that require the burning of fossil fuels for their production and distribution.

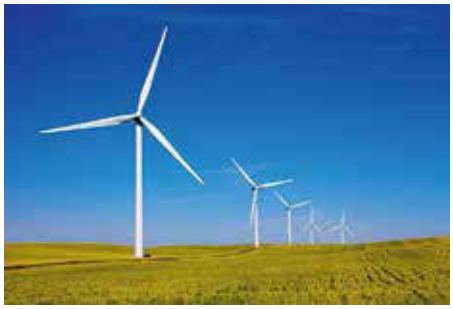

FIGURE 7.57 Wind energy is one of several alternative energy sources that do not produce greenhouse gases.

Removing and storing carbon dioxide

Geosequestration is a process that involves separating carbon dioxide from other flue gases in fossil fuel power stations, compressing it and piping it to a suitable site. At least 65 suitable sites (for example, depleted oil and gas wells) have been identified in Australia that are capable of taking up to 115 million tonnes of carbon dioxide each year.

Research on this process dates back to the 1970s. Although considerable problems exist with the technology, there is renewed interest in further developing it.

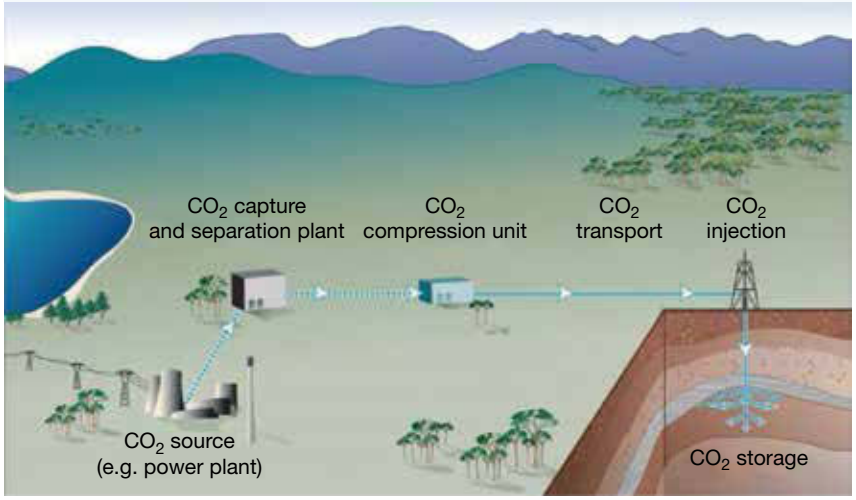

FIGURE 7.58 If carbon dioxide can be removed from the atmosphere and stored, its concentration in the atmosphere could be reduced.

It is hoped that it may be used to remove carbon dioxide from the atmosphere and hence reduce global warming.

Sustainable forests

We live in a consumer society. The things we want and need often require large amounts of energy to manufacture and consequently result in the emission of carbon dioxide into the atmosphere. Scientists in the forestry and related industries have suggested one way to reduce carbon dioxide emissions is to produce and use wood products that have been grown under sustainable forest management strategies. Nick Roberts, Forests NSW chief executive, is passionate about the role that sustainably harvested native forests can play in combating climate change. The view that wood products produced under this sustainable management have the potential to maintain or increase forest carbon stocks is also supported by the IPCC.

geosequestration the process that involves separating carbon dioxide from other flue gases, compressing it and piping it to a suitable site

In 2009, Fabiano Ximenes, a forest research scientist, and his colleagues from the NSW Department of Primary Industries (DPI) analysed the carbon content of paper and wood products in landfill and found that at least 82 per cent of the carbon originally in the sawn timber remained stored in the wood.

This research suggested that wood products could act as a carbon 'sink', not only during use, but even after disposal. Carbon sinks are natural sites that absorb high levels of carbon, and so remove it from the atmosphere.

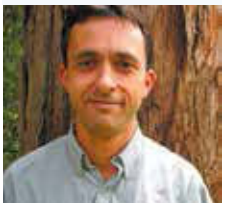

FIGURE 7.59 Fabiano Ximenes

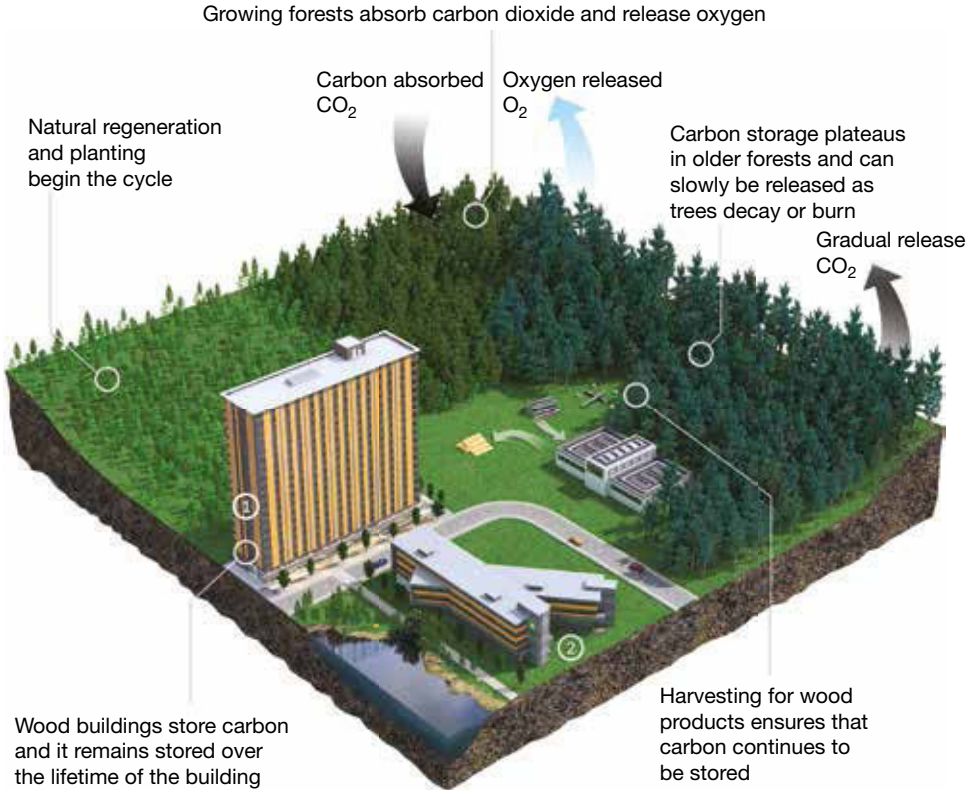

FIGURE 7.60 How carbon stored in wood can be locked away, rather than being released into the atmosphere. Would burning wood also be another way to store carbon?

Investigating methane emissions by animals

Australian agriculture accounts for about 16 per cent of our national greenhouse emissions, and 67 per cent of this is methane emissions from livestock.

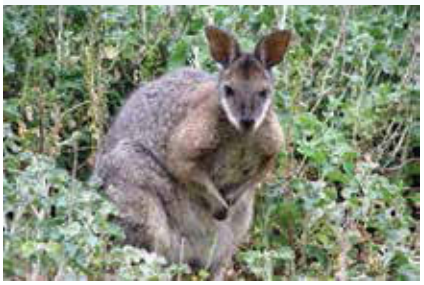

FIGURE 7.61 The Tammar wallaby

CSIRO Livestock Industries (CLI) is conducting research that aims to characterise the microbiome (assortment of microbes in the foregut) of Australian marsupials such as the Tammar wallaby (*Macropus eugenii*).

One project involves **metagenomics**, a technology that combines DNA sequencing with molecular and computational biology. This technology is being used by the scientists to study methanogens — bacteria that are involved in breaking down plant fibre in the wallaby's gut.

While these bacteria produce methane, the levels are a lot lower than those produced by cows and sheep. CSIRO's research may lead to discoveries about why marsupials produce far fewer greenhouse emissions than cows and sheep, and contribute to new biotechnologies that may help us to reduce agricultural greenhouse emissions.

metagenomics technology that combines DNA sequencing with molecular and computational biology

The Kyoto Protocol

In 1997, at a meeting in the city of Kyoto, Japan, many governments signed a document known as the **Kyoto Protocol**. The document was a historic agreement to reduce the amount of carbon dioxide and greenhouse gases produced by industrialised nations.

It set targets for reduction of greenhouse gas production up to the year 2012. The targets varied from nation to nation according to a number of factors, including the nation's stage of industrial development. For example, the target for the United States was a reduction of 7 per cent from 1990 levels. For Japan and Canada, it was a reduction of 6 per cent. For the Russian Federation and New Zealand, it was 0 per cent. Overall, developed, industrialised nations were to reduce their annual emissions by an average of 5.2 per cent by 2012.

However, a signature on the Kyoto Protocol was only an agreement in principle and was not legally binding. The agreement could not come into force until countries producing more than 55 per cent of the world's greenhouse gases confirmed their commitment by ratifying the agreement, thus formally agreeing to the targets set. Reaching this level of 55 per cent took until February 2005. Australia did not ratify the Kyoto Protocol until 2007. The United States refused to ratify it and dropped out in 2001. The United States felt the agreement was unfair because it placed a greater burden on industrialised nations to limit emissions, and this would hurt their economy.

The signing of the Kyoto Protocol marked the beginning of ongoing cooperation between most of the world's nations to reduce emissions of carbon dioxide and other greenhouse gases and slow down global warming. Regular conferences are held with the support of the United Nations to monitor progress and review targets.

In December 2012, the Kyoto Protocol was extended and became the **Doha Amendment**. This amendment added new emission reduction targets for the period 2012 to 2020 and was adopted by most of the parties of the Kyoto Protocol.

Kyoto Protocol an international agreement with the goal of reducing the amount of greenhouse gases produced by industrialised nations

Doha Amendment change made to the Kyoto Protocol that added new carbon emission targets

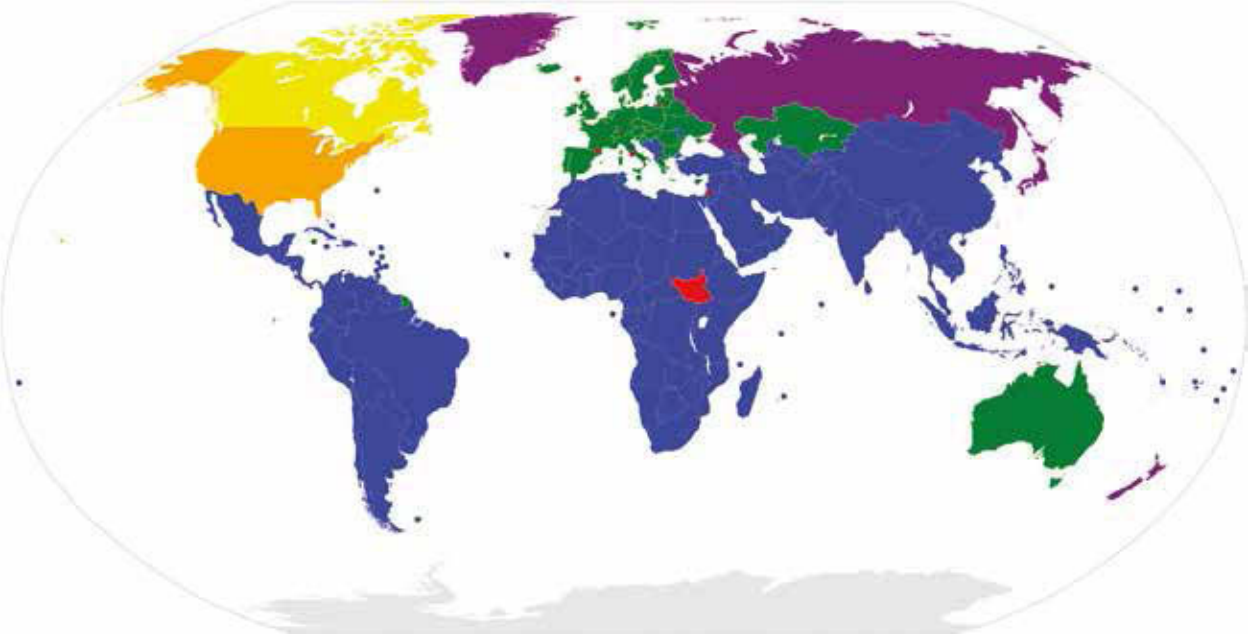

FIGURE 7.62 Different involvements around the world in the Kyoto Protocol and Doha Amendment

- Nations without targets (developing countries)
- Nations not part of protocol
- Nations with targets during Doha Amendment
- Nations with targets during Kyoto Protocol but not Doha Amendment
- Nations that signed initially, but did not consent to targets
- Nations that had targets in the Kyoto Protocol, but pulled out of the Doha Amendment

The Doha Amendment only lasted until 2015 when the **Paris Agreement** came into effect. This agreement was adopted by nearly every nation in a bid to address climate change and the effects it was having on the globe. Nations committed to limiting global warming to below 1.5 °C. As of 2020, nearly all countries had also ratified and agreed to all conditions of the agreement (except eight nations). In November 2019, the United States of America officially declared their intention to withdraw from the agreement by the end of 2020.

DISCUSSION

Earth's nine lives

Is it time to think about our relationship with our environment in a new way? Researchers at the Stockholm Environment Institute in Sweden have identified nine planetary life-support systems that provide planetary boundaries that they argue should be adhered to in order to live sustainably. These are:

- rate of biodiversity loss
- climate change
- nitrogen and phosphorus cycles
- stratospheric ozone depletion
- atmospheric aerosol loading
- chemical pollution
- ocean acidification
- fresh-water use
- change in land use.

What are some changes that need to occur in each of these areas in order for humans to live sustainably?

on Resources

Weblink United Nations climate change parties

7.6.2 Biospherics

If humans are to colonise other planets such as Mars, we would need to develop viable biospheric systems that use physical and chemical techniques to recycle clean air and fresh water and remove accumulating wastes. As biospheric systems increase in size, however, the basic concepts of cycling of elements and the importance of biodiversity have direct implications on a number of different issues. These include global warming, the protection of endangered species, sufficient food supplies, effective waste removal and clean water requirements.

In the early 1980s, John Allen and a number of colleagues formed Space Biospheres Ventures. John and his team designed and built an artificial world — Biosphere 2 — to develop a closed ecological system for research and education. It was named Biosphere 2 not because it was the second artificial world created, but because the first biosphere, Biosphere 1, is the Earth itself.

Paris Agreement an agreement between nations to reduce the global average temperature increase

SCIENCE AS A HUMAN ENDEAVOUR: Biosphere 2

Biosphere 2 was designed as an eco-technological model for space exploration and colonisation. This bioengineered facility was intended to grow food, cleanse the air, and recirculate and purify water for its inhabitants. This was to be achieved without exchange of materials (including atmospheric gases) with the outside world. The purpose of this cyber-Earth was for scientists to gather information to assist in the development of strategies to solve some of Earth's environmental problems and the hurdles of developing human colonies in space.

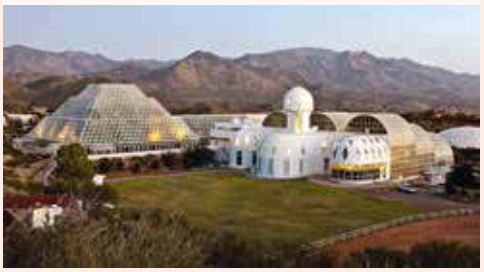

FIGURE 7.63 Biosphere 2, southern Arizona

Biosphere 2 covers 13 000 square metres, has 6500 windows and contains living quarters and greenhouses containing food crops. Five different artificial environments are enclosed within the structure: a desert, a salt marsh, a tropical savanna, an ocean and a rainforest to represent the different biomes.

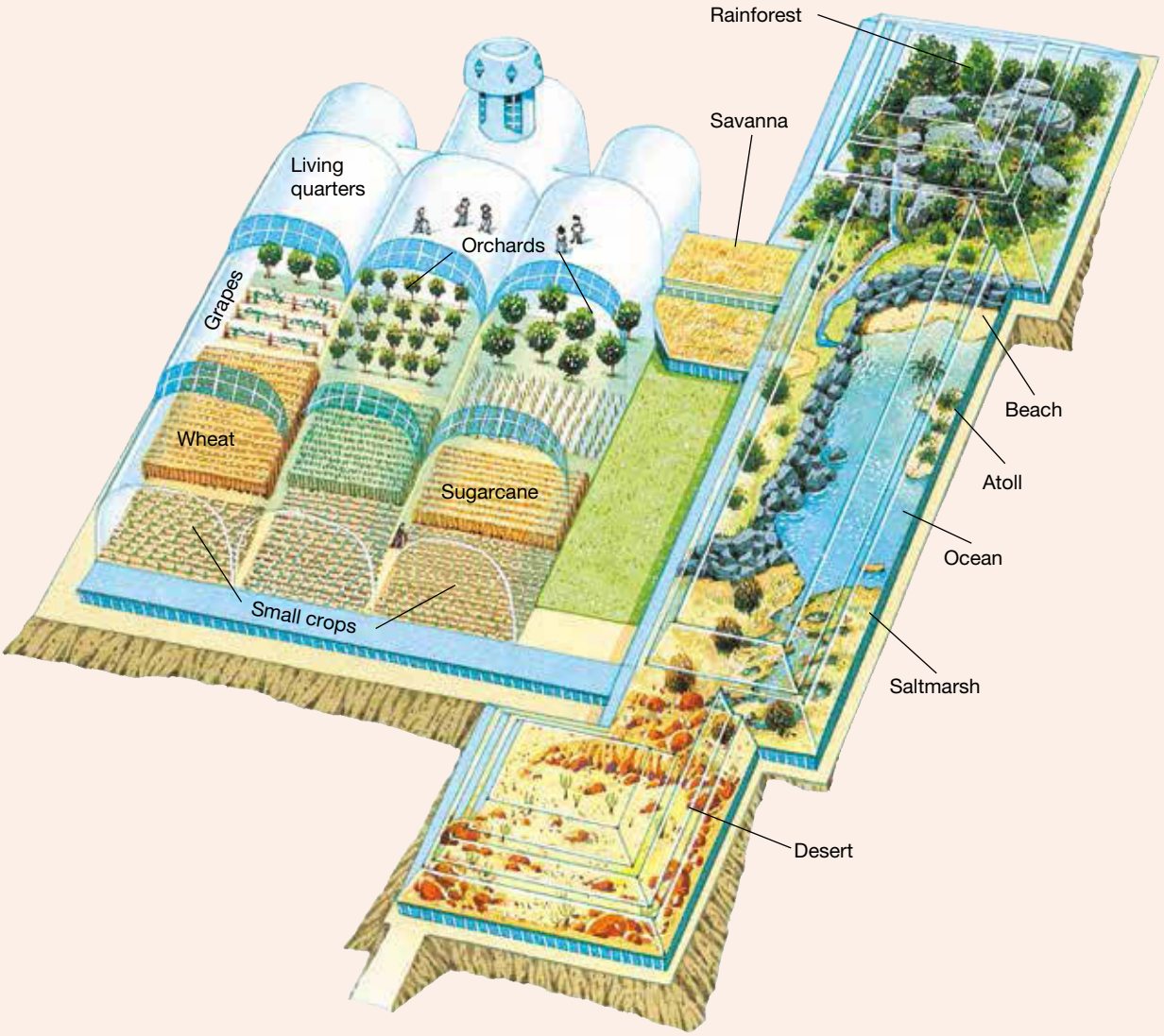

FIGURE 7.64 Plan of Biosphere 2. The glass and structure components acted as a filter for incoming solar radiation so that almost all UV radiation was absorbed.

The experiment begins

Shortly after sunrise on 26 September 1991, eight people and 3800 species of plants and animals were locked inside this artificial world for two years. Worldwide, millions of television viewers watched. The crew had been prepared by years of training and working on developing systems for Biosphere 2. They had also had nine preliminary one-week semi-closed experiments over the previous five months.

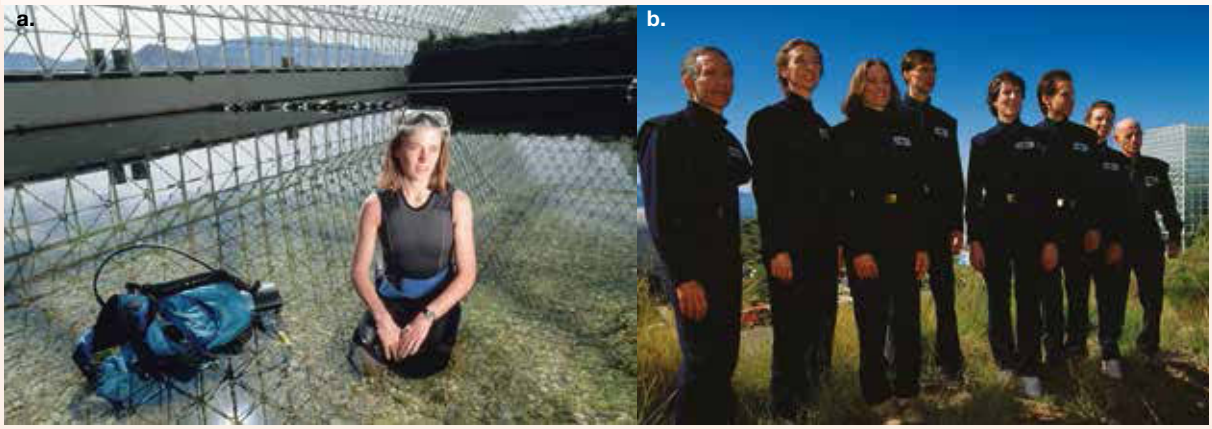

FIGURE 7.65 **a.** Abigail Alling stopped her graduate work at Yale University on blue whales to enter Biosphere 2 as the manager of oceans and marshes. She created and operated the world's largest artificial ecological marine system, a mangrove marsh and ocean coral reef, for the Biosphere 2 project. **b.** Alling was one of the original eight people to live inside Biosphere 2.

Gasping for oxygen

By the end of the first year of their mission, the Biospherians reported deteriorating air and water quality. Oxygen concentrations in the air had fallen from 21 per cent to 14 per cent. This oxygen level was barely enough to keep them alive and functioning. At the same time, carbon dioxide concentrations were undergoing large daily and seasonal variations and nitrous oxide in the air had reached mind-numbing levels. In January 1993, fresh air was pumped in to replenish the dome's atmosphere and rescue the inhabitants. Investigations indicated that the missing oxygen was being consumed by microbes in the excessively rich food crop soil.

It was very fortunate that the fresh concrete used in the structure's construction absorbed carbon dioxide released by microbial metabolism. If this carbon dioxide sink hadn't been available, the air would have become unbreathable much earlier.

DISCUSSION

During the crew's time in Biosphere 2, a solar eclipse occurred in 1992. The crew were glued to monitors at this time, observing oxygen levels. Why were they so fixated on this?

More carbon cycling

One of Arizona's cloudiest seasons on record occurred between October 1991 and February 1992. The carbon dioxide concentration inside Biosphere 2 rose to about 3400 ppm (parts per million). The combination of this effect and an unusually dark cloudy period in the last week of December greatly reduced photosynthesis. During this period, the rise in carbon dioxide was kept below 4000 ppm by the operation of a recycler, which captured carbon dioxide and precipitated it into calcium carbonate (limestone). The calcium carbonate could later be released into the air by heating the limestone. This experience provided an insight into how to maximise photosynthesis and minimise soil respiration. Hence, Biosphere 2's goal to maintain its atmosphere was achieved despite the low light conditions.

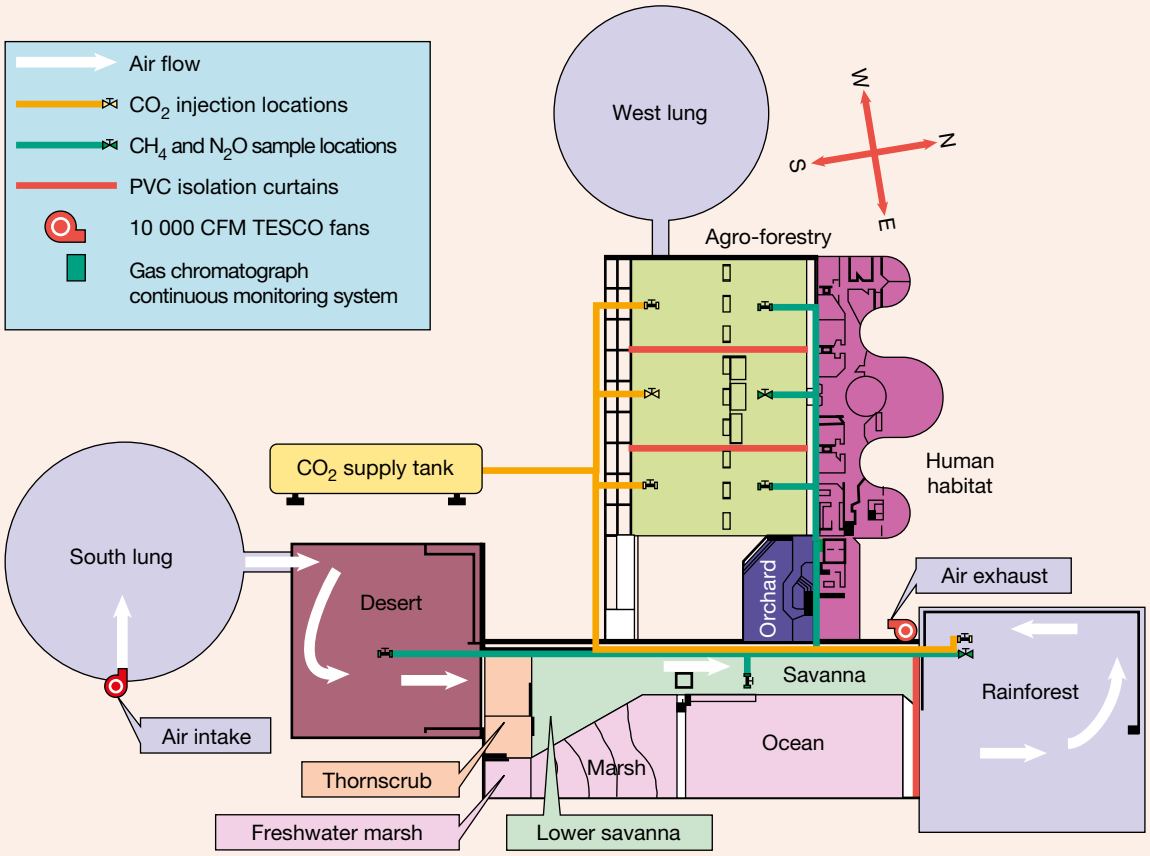

FIGURE 7.66 Air flow and carbon dioxide movement through Biosphere 2

Getting hungry

Ideally, the chemical-free agriculture system inside Biosphere 2 recycled all human and domestic animal waste products. It also initially included dozens of crop varieties to provide nutritional balance and allow for crop rotation. Biosphere 2, however, encountered considerable food production problems.

Due to unexpected crop failures, far less food was produced than had been projected. Only 60 per cent of the sunlight made it through the glass pane of Biosphere 2's space frame. Cloudy days also reduced the light available to plants for photosynthesis. A combination of unprecedented cloudy weather for the second straight year (20 per cent below the low rate of sunshine for 1992) and increased insect pest problems contributed to reduced food production.

Meat was a rare commodity that crew members ate only once a week. Coffee was only consumed once every fortnight because it was considered non-essential so not much space was allocated to it. When the mission ended, the average weight loss per person was around 13 kilograms and, interesting enough, the crew lost the enzymes needed to digest meat because they ate so little of it while locked away!

Survivors

Of the 25 introduced vertebrate species, 18 became extinct. All of the insect pollinators died, which prevented most plants from producing seeds. This led to food supplies falling to dangerous levels. Weedy vines flourished in the carbon-rich atmosphere and threatened to choke out more desirable plants. Although the majority of insects disappeared, ants and cockroaches thrived and overran everything, including workers.

int-5890

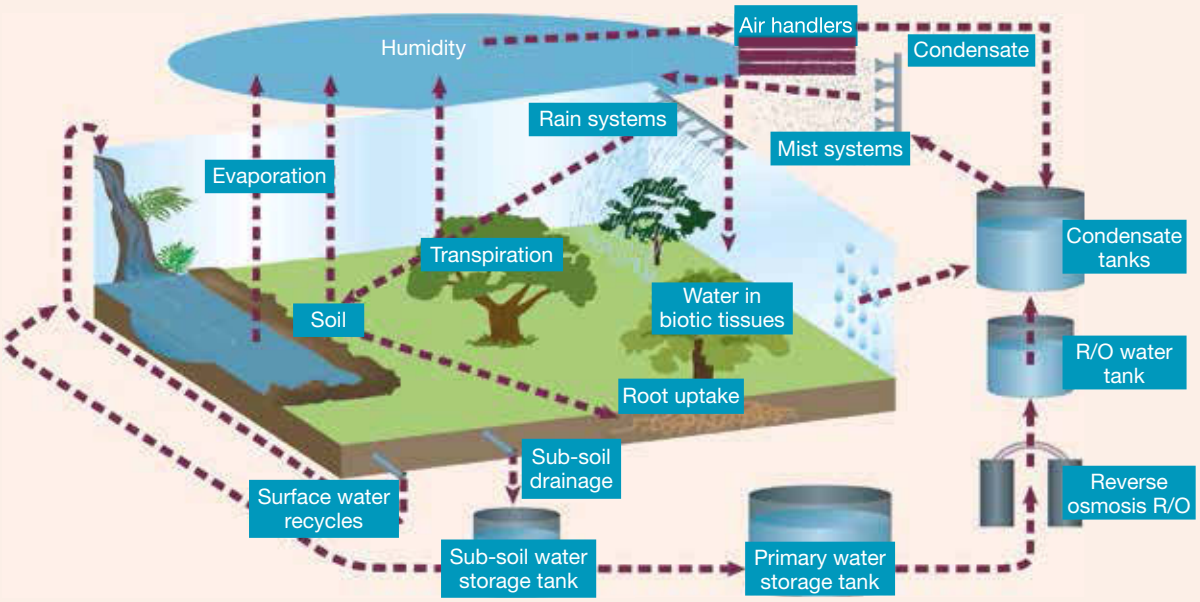

FIGURE 7.67 Water was conserved inside the Biosphere 2 wilderness environments. Condensation, artificial rain or irrigation (by sprinkler systems), evaporation, transpiration and sub-soil drainage were the major internal water cycling components.

Other uses of Biosphere 2

Other experiments in Biosphere 2 include flushing it with carbon dioxide and using it to predict the Earth's future.

Because carbon dioxide is a fundamental requirement for photosynthesis, scientists have long suspected that higher carbon dioxide levels will fuel extra plant growth. Some of them have even suggested that rising carbon dioxide levels may boost global harvests. Other scientists have suggested that trees and shrubs around the world will help alleviate the problems of global warming by soaking up some of the additional carbon dioxide. This brings some thought-provoking questions to mind:

- If extra plant growth does appear, will all crop plants be affected in the same way; if not, what are the implications?
- If extra carbon is taken up by the natural biosphere, how long will it stay there?
- What would happen if the carbon dioxide quickly went into the soil and was then returned to the atmosphere?
- Will the carbon dioxide be safely locked up in the forests?
- Are there carbon dioxide levels that may kill off trees and shrubs, resulting in release of their accumulated carbon in one catastrophic burst?
- How long (and with what effects) can a group of people live in an artificial closed system?
- Does the experience of Biosphere 2 bring us any closer to living on Mars?

The future of Biosphere 2

As of 2007, the research of Biosphere 2 was taken over by the University of Arizona after the site had been sold two years earlier. Research continues to occur around using the artificial ecosystem to support life. Biosphere 2 is also open for tours for individuals wishing to explore the world's largest closed system.

elog-0576

INVESTIGATION 7.5

How much oxygen is produced in a closed system?

Aim

To explore the amount of oxygen produced in a closed system

Materials

- plant (a small plant already growing and potted is best)
- large container or jar that can be closed to create a closed system (something like a soft drink bottle cut and resealed works well)
- large measuring cylinder
- large beaker
- water
- soil
- tubing
- sealant (silicone, for example)

Method

1. Place a plant in the container, ensuring the soil has ample water and nutrients to allow for growth.
2. Seal the container.
3. Allow for the plant to sit in the closed system for a day.
4. Carefully fill a measuring cylinder with water and record the volume.
5. Fill a large beaker with water (ensure the beaker is large enough that your hand, tubing and measuring cylinder can all comfortably fit).
6. Seal the measuring cylinder.
7. The next two stages must be done quickly, so make sure you are set up. Place the tubing in the container with the plant (ensure that oxygen can only escape through the tubing and that everything is sealed).
8. Place the sealed measuring cylinder of water upside-down in the beaker of water. Carefully pull the seal off and place the other end of the tubing in the measuring cylinder (only a centimetre or two in).
9. The oxygen produced will displace the water. Record the displacement of the water every 10 seconds, until the volume stays at a fixed point.

Results

Construct a table and note down your observations.

Discussion

1. Why was an upside-down measuring cylinder used?
2. Is oxygen able to be produced in a closed system?
3. Why was this system closed?

Conclusion

Write a conclusion for your investigation, linking back to your aim.

on Resources

eWorkbooks	Slowing global warming (ewbk-4855) A dome away from home (ewbk-4857)
Video eLesson	Biosphere 2, southern Arizona (eles-2912)
Interactivity	The survival game (int-0217)
Weblink	Biosphere 2
assesson	Additional automatically marked question sets

7.6 Exercise

learnON

To answer questions online and to receive **immediate feedback** and **sample responses** for every question, go to your learnON title at www.jacplus.com.au.

Select your pathway

LEVEL 1	LEVEL 2	LEVEL 3
Questions	Questions	Questions
1, 3, 4, 7, 9	2, 5, 8, 12, 13	6, 10, 11, 14, 15

Remember and understand

1. Suggest why no-one can be certain about the actual consequences of global warming.
2. If we can't be certain about the consequences of global warming, why bother about it?
3. Identify the following statement as true or false. Provide reasons for your response.
   Within Biosphere 2 water was cycled through condensation, artificial rain, evapotranspiration and sub-soil drainage.
4. What is geosequestration and why is it important?
5. What is metagenomics? What is it used for?
6. Suggest how manufacturing and using wooden products that have been produced using sustainable management may help fight global warming.
7. Explain why CSIRO scientists are studying Tammar wallabies in their research related to global warming.

Apply and analyse

8. Explain why it is necessary for the Australian government to create legislation to address the problem of global warming.
9. Explain why you would expect an increase in carbon dioxide levels and a decrease in oxygen levels if a large number of people entered Biosphere 2.
10. Consider Biosphere 2.
    a. Why was Biosphere 2 not called Biosphere 1?
    b. List the five different artificial environments enclosed within Biosphere 2.
    c. Describe the purpose of Biosphere 2.
    d. State one way in which Biosphere 2 is similar to Earth.
    e. Why was it fortunate that the fresh concrete in the structure absorbed carbon dioxide?
    f. What improvements might be made to a hypothetical Biosphere 3?

Evaluate and create

11. Research the Kyoto Protocol, Doha Amendment and Paris Agreement.
    a. Why was each of these important?
    b. Create a Venn diagram to summarise the similarities and differences between the three agreements.
    c. Does any evidence suggest a further agreement that may occur in upcoming years? Explain your response.
12. SIS Wind energy is another alternative source of energy; however, this technology also has some negative aspects. Do the positives outweigh the negatives? Research two of these issues (using data where appropriate) and discuss how you would go about resolving them.
13. SIS Write a report on the experience, use and findings of the Biosphere 2 project.
14. SIS Due to the moist, artificially generated climate, shrubs and grasses, rather than desert plants, overran the desert area.
    a. Suggest why this occurred.
    b. If you were the scientist assigned to solve this problem, suggest how you could increase the number of desert plants. Write a clear experimental method to test this.
15. SIS Research the Paris Climate agreement.
    a. Summarise the aims of this agreement.
    b. Do you believe all nations should sign this agreement? Justify your response.
    c. What are some ways that you can individually act to help met the goals of the Paris agreement?

Fully worked solutions and sample responses are available in your digital formats.

7.7 Thinking tools — Fishbone diagrams

7.7.1 Tell me

What is a fishbone diagram?

A fishbone diagram is also known as a cause and effect diagram. It groups and categorises different causes under main cause groups, allowing the different factors leading to a specific effect to easily be seen.

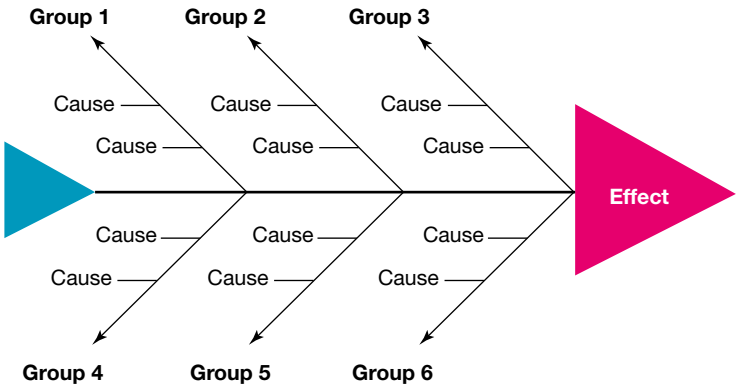

FIGURE 7.68 The structure of a fishbone diagram

7.7.2 Show me

In order to create a fishbone diagram, you should:

1. Write down as many causes as you can that can lead to a certain event.
2. Sort these causes into different groups, trying to have no more than three causes per group.
3. Determine the order of the cause groups (if any).
4. Draw the fishbone structure — try to use a large sheet of paper so you have lots of room to write on each 'bone'.
5. Fill in your information in your fishbone diagram. On each bone, place the name of the group at the end or along the bone, and each of the causes coming off this.

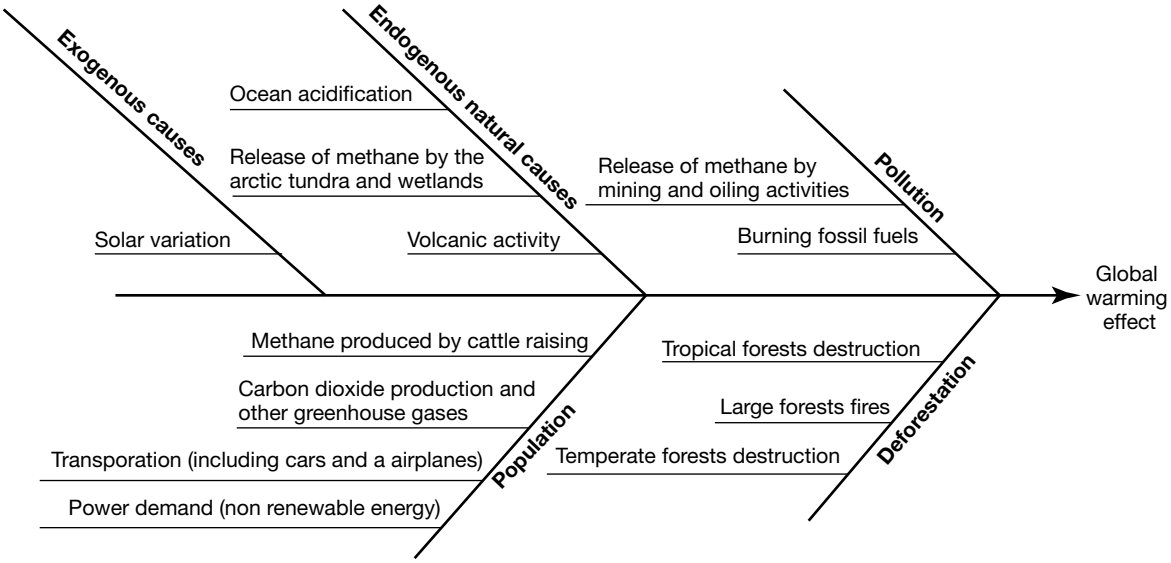

FIGURE 7.69 A fishbone diagram showing causes of global warming

Figure 7.69 shows an example of a fishbone diagram for global warming.

7.7.3 Let me do it

7.7 ACTIVITIES

1. Create fishbone diagrams for the following events.
   a. Influences of the variation of climate
   b. Ozone depletion
   c. Changing biodiversity
   d. Carbon and nitrogen levels in the atmosphere
2. Read the following article. Using the information in the article, create a fishbone diagram showing the link between causes and the effect of developing the new type of washing machine.

Wash clothes with thin air

It could be a godsend for drought-stricken communities — a washing machine that needs no water or powder yet cleans clothes in a jiffy.

Scientists in Singapore have invented a revolutionary appliance called the Airwash and it has already caught the eye of one major manufacturer.

The machine works by blasting dirty clothes with jets of air primed with negative ions, which have the effect of clumping dust together, deactivating bacteria and neutralising odours.

The result, the inventors claim, is clean, fresh-smelling clothes that come out of the machine completely dry — meaning an end to clothes lines and perhaps even a death knell for the tumble dryer.

And since no water is involved, fabrics unsuitable for conventional machines — such as leather and suede — can be washed at home instead of having to be dry cleaned.

Negative ions are molecules that have gained an electric charge. Odourless, tasteless and invisible, they are created when molecules in the atmosphere break apart due to fast-moving air and sunlight. In nature, they are found in invigorating environments such as pine forests and where breaking waves pound the seashore.

The Airwash is inspired by the way clothes used to be beaten against river rocks near waterfalls, which are another of nature's negative-ion generators. A prototype has been built by Gabriel Tan and Wendy Chua of the National University of Singapore and Electrolux is watching closely.

The average householder spends nine months in a lifetime doing the washing and the Airwash designers believe any machine that makes the chore easier will be welcomed.

Mr Tan said: 'But as well as being boring, laundry uses up scarce water supplies and pollutes with chemical detergents.'

Source: UK white goods (www.ukwhitegoods.co.uk/appliance-industry-news/226-washing-machine-news/1565-washclotheswiththinair)

Fully worked solutions and sample responses are available in your digital formats.

7.8 Project — Fifty years later

7.8.1 Scenario

Consider the following.

- **260 million years BCE:** A massive volcano in what is presently China erupts, causing atmospheric and oceanic changes and leading to the extinction of 95 per cent of life in the oceans and 70 per cent of land-based life.
- **95 million years BCE:** Undersea volcanic activity triggers a mass extinction of marine life and buries a thick mat of organic matter on the sea floor.
- **72 000 BCE:** The Lake Toba volcano in Indonesia ejects nearly 3000 cubic kilometres of material into the atmosphere, cutting off much of the sun's light to the Earth's surface and for so long that 50 per cent of humanity dies out.
- **2000 CE:** The UK science program **Horizon** uses the term **supervolcano** to describe volcanoes capable of massive eruptions covering huge areas with lava and ash and causing long-term weather effects and mass extinctions.
- **2030 CE:** The supervolcano under Yellowstone National Park erupts cataclysmically, destroying half of the US and changing the Earth's atmosphere and surface conditions for centuries to come.

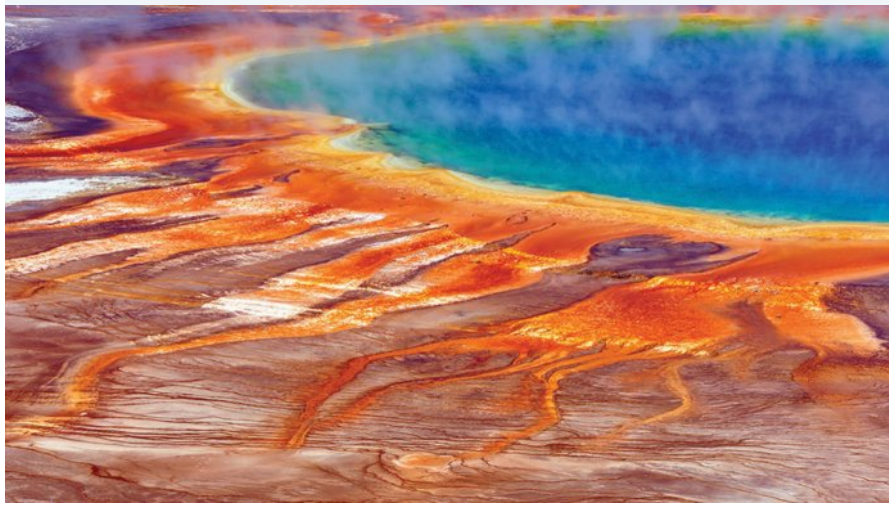

FIGURE 7.70 Grand Prismatic Spring in Yellowstone National Park

The year is now 2080. Fifty years after the eruption, the gases and ash that the eruption produced, as well as the destruction of large sections of land, have affected the critical environmental cycles of the Earth's environments, and human civilisation has had to change its ways in order to survive. Some things remain the same, though — we still have radio and television of a sort. Not surprisingly, with the 50th anniversary of the Yellowstone eruption (or 'Y-day', as it is known) coming up, lots of TV programs will be focusing on the critical event that changed our world forever.

7.8.2 Your task

As part of a small documentary film company, you will produce a 5-minute segment for a special edition of a TV science show that will be aired on the 50th anniversary of Y-day. In this segment, a science journalist will interview a variety of experts in a retrospective of what happened on Y-day, how the environment has changed over the 50 years since the eruption, and what humanity can expect to happen in the next 50 years.

on Resources

ProjectsPLUS The fifty years after (pro-0115)

7.9 Review

Access your topic review eWorkbooks

Topic review Level 1	Topic review Level 2	Topic review Level 3
ewbk-4859	ewbk-4861	ewbk-4863

on Resources

7.9.1 Summary

Global systems

- The biosphere is the life support system of Earth and consists of the atmosphere, lithosphere, hydrosphere and biota.
- The ozone layer, found in the stratosphere, absorbs ultraviolet radiation.
- The surface of the planet is divided into biomes, which are regions influenced by environmental factors that determine the type of vegetation that will survive.
- Several cycles work together to support life on Earth; these include the carbon, nitrogen, phosphorus and water cycles.
- Human activities are having an effect on Earth's cycles, including through clearing forests, releasing harmful chemicals from the burning of fossil fuels and propellants, an increasing population and mining.

Climate patterns

- The variation of climate over Earth's surface is influenced by the tilt of Earth's axis, the differing abilities of land and water to absorb and emit radiant heat, and the features of the land.
- Ocean currents are determined by the temperature differences between the tropics and poles and the Earth's rotation.
- The direction of prevailing winds is affected by several factors, including latitude, rotation of the Earth, ocean currents and altitude.
- Due to the levels of carbon dioxide in the atmosphere, the ocean currents and wind patterns are changing.

Climate change

- Greenhouse gases help keep the Earth at the right temperature to support life. However, global warming is threatening the survival of all life due to the enhanced greenhouse effect.
- Rises in carbon emissions and methane are increasing the Earth's temperature.
- Chlorofluorocarbons (CFCs) greatly damage the ozone layer. As a result, the Montreal Protocol was introduced to limit the use of CFCs.

Biodiversity and climate change

- The climate is sensitive to small changes in the concentration of carbon dioxide. Changes in the climate also affect other organisms, which can have an impact on genetic, species and ecological diversity.
- Increases in the Earth's temperature will lead to a rise in ocean levels as ice and glaciers melt.

Cool solutions

- By separating carbon dioxide from other gases (geosequestration), it can then be stored underground, reducing the amount of carbon dioxide in the atmosphere.
- By growing sustainable forests, less carbon dioxide is released into the atmosphere.
- The Kyoto Protocol was adopted in 1997 by many countries in order to reduce greenhouse emissions. In 2012, this became the Doha Amendment until, in 2015, the Paris Climate Agreement came into effect.
- Viable biospheric systems are required if humans wish to colonise other planets in the future. Biosphere 2 was a bioengineered facility created to test if inhabitants could survive in the facility without exchanging any materials with the outside world.

7.9.2 Key terms

acid rain rainwater, snow or fog that contains dissolved chemicals that make it acidic

atmosphere the layer of gases around the Earth

biodiversity total variety of living things on Earth

biomes regions of the Earth divided according to dominant vegetation type

biosphere the life-support system of the Earth, containing the atmosphere, lithosphere, hydrosphere and biota

biota the living things within a region or geological period

cellular respiration the chemical reaction involving oxygen that moves the energy in glucose into the compound ATP

climate sensitivity the measure of temperature change in the climate, dependent on the amount of carbon dioxide released into the atmosphere

convection currents process of heat transfer in gases and liquids in which lighter and hotter materials rise, and cooler and denser materials sink

deforestation the process of clearing trees to convert the land for other uses

desertification the process in which fertile regions become more dry and arid

Doha Amendment change made to the Kyoto Protocol that added new carbon emission targets

enhanced greenhouse effect an intensification of the greenhouse effect caused by an increase in greenhouse gases in the atmosphere

extinction complete loss of a species when the last organism of the species dies

gene pool the total genetic information of a population, usually expressed in terms of allele frequency

geosequestration the process that involves separating carbon dioxide from other flue gases, compressing it and piping it to a suitable site

global warming the observed rise in the average near-surface temperature of the Earth

greenhouse effect a natural effect of the Earth's atmosphere trapping heat, which keeps the Earth's temperature stable

greenhouse gases gases found in the atmosphere that contribute to the greenhouse effect, trapping the Sun's heat

hydrosphere Earth's water from the surface, underground and air

ice cores samples of ice extracted from ice sheets containing a build-up of dust, gases and other substances trapped over time

Kyoto Protocol an international agreement with the goal of reducing the amount of greenhouse gases produced by industrialised nations

landfills areas set aside for the dumping of rubbish

lithosphere the outermost layer of the Earth; includes the crust and uppermost part of the mantle

metagenomics technology that combines DNA sequencing with molecular and computational biology

Montreal Protocol an international agreement with the goal of reducing and eliminating the use of substances such as CFCs that contribute to the depletion of the ozone layer

ozone layer a layer in the stratosphere, about 25 km above Earth, that has high concentrations of ozone gas

paleoclimate the climate at a specific point in geological history

Paris Agreement an agreement between nations to reduce the global average temperature increase

permafrost ground that is frozen for at least two continuous years

photosynthesis food-making process in plants that takes place in chloroplasts, and uses carbon dioxide, water and energy from the Sun

prevailing winds winds most frequently observed in each region of the Earth

radiant heat heat transferred by radiation, such as from the Sun to the Earth

remote sensing data collection about Earth's biosphere completed from space by devices such as satellites

stratosphere the second layer of the atmosphere up to about 55 km above the Earth's surface, between the troposphere and the mesosphere

troposphere the layer of the atmosphere closest to the Earth's surface, containing closely packed particles of air

on Resources

Digital document	Key terms glossary (doc-34941)
eWorkbooks	Study checklist (ewbk-4865) Literacy builder (ewbk-4866) Crossword (ewbk-4868) Word search (ewbk-4870)
Practical investigation eLogbook	Topic 7 Practical investigation eLogbook (elog-0566)

7.9 Exercise

learnON

To answer questions online and to receive **immediate feedback** and **sample responses** for every question, go to your learnON title at www.jacplus.com.au.

Select your pathway

LEVEL 1	LEVEL 2	LEVEL 3
Questions 1, 2, 4, 5, 11	Questions 3, 6, 7, 9, 13	Questions 8, 10, 12, 14, 15

Remember and understand

1. Identify whether each of the following statements is true or false. Justify any false responses.
   a. Palaeoclimates offer a unique perspective in that they can show the wide range of climates over various time scales, and transitions between them.
   b. No-one can be certain about the actual consequences of global warming because so many variables influence climate that computer modelling cannot provide completely accurate predictions.
   c. The biosphere includes all of the ecosystems on Earth.
   d. Ocean currents are the result of the temperature difference between the tropics and poles, and the Earth's rotation.
   e. Following the process of photosynthesis, high levels of carbon dioxide are released from the atmosphere.
   f. CFCs are important molecules to help increase the amount of ozone molecules in the atmosphere.
2. Match the following terms to the correct definition.

Terms	Definition
a. Atmosphere	A. The rising temperature of the Earth
b. Lithosphere	B. Earth's water from the surface, underground and air
c. The greenhouse effect	C. The maintenance of the Earth's temperatures by the atmospheric gases
d. Global warming	D. The layer of gases around the Earth
e. Biosphere	E. The outermost layer of the Earth
f. Hydrosphere	F. The life support system of the Earth, containing the atmosphere, lithosphere, hydrosphere and biota
g. Troposphere	G. The layer of the atmosphere closest to the Earth's surface
h. Biota	H. The living things within a region or geological period

3. Describe the relationship between the atmosphere, lithosphere, hydrosphere and biota. You may wish to construct a diagram to show this.
4. Identify each of the following greenhouse gases.
   a. The greenhouse gas associated with sources such as aerosols, refrigerators, plastic foam production and dry-cleaning
   b. The greenhouse gas associated with sources such as bacteria in fertilisers and burning fossil fuels
   c. The greenhouse gas associated with sources such as rice paddies, livestock (for example, cows), bacteria in bogs and landfill
   d. The greenhouse gas associated with sources such as deforestation, decomposition, burning fossil fuels and cellular respiration
5. Define the following terms.
   a. Climate sensitivity
   b. Enhanced greenhouse effect
   c. Species diversity
   d. Stratosphere
6. a. Outline four ways in which humans may contribute to the enhanced greenhouse effect.
   b. Provide suggestions for how we can reduce our impact on the enhanced greenhouse effect.

Apply and analyse

7. Construct a diagram showing the carbon cycle. Provide a brief statement outlining the importance of each of the components of the cycle.
8. Describe the relationships between each set of terms provided.
   a. Species, biodiversity, biodiversity loss, threatened, endangered, extinct, mass extinction
   b. Biosphere, lithosphere, hydrosphere, biota, atmosphere, troposphere, stratosphere
   c. Stratosphere, climate change, greenhouse gas, fossil fuels, global warming, carbon dioxide, methane, nitrous oxide, biodiversity loss, enhanced greenhouse effect, cellular respiration, lithosphere
   d. Carbon cycle, photosynthesis, cellular respiration, carbon dioxide
   e. Ozone layer, ozone hole, CFCs, stratosphere
   f. Greenhouse effect, enhanced greenhouse effect, global warming
9. Using the knowledge you have gained from this topic, comment on the following statement: Constantly changing physical, chemical and biological cycles have contributed to the survival of various forms of life on Earth. Our life-support systems are not in good shape.
10. a. What is meant by biodiversity and why is loss of biodiversity a concern?
    b. Explain how invasive species introduced from overseas can affect the biodiversity of Australian flora and fauna.
11.

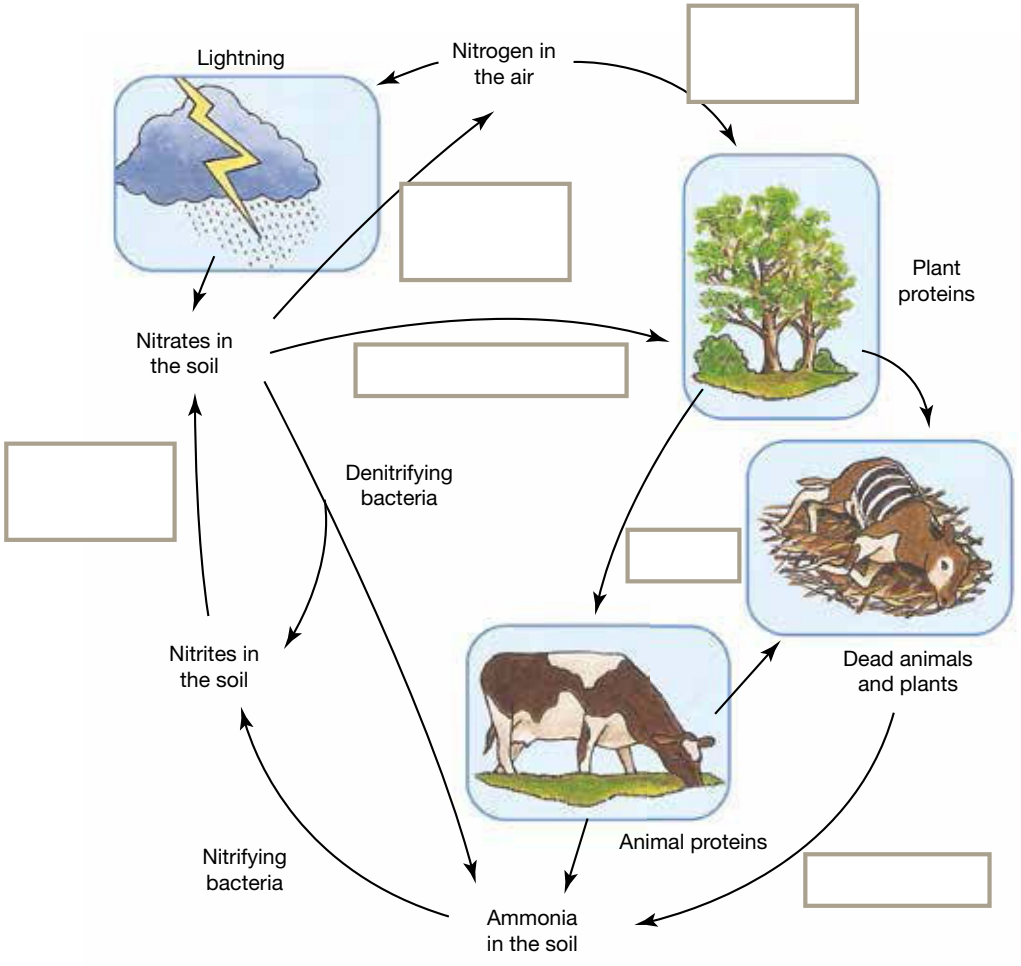

Copy the provided figure and then use the following terms to complete the links: Nitrifying bacteria, Uptake by roots, Denitrification, Decomposition, Feeding, Nitrogen-fixing bacteria.

Evaluate and create

12. a. The mountain pygmy possum is restricted to an area of 6 km^2 in the Australian Alps. Suggest how such a restricted habitat may influence its chances of survival.
    b. Suggest abiotic and biotic factors that may affect this possum.
    c. Suggest how warmer temperatures and reduced snow may affect its lifestyle. Be specific in your response by including examples of different scenarios.
    d. What is meant by the term *extinction*?
    e. If this species were to become extinct, suggest implications for other organisms within its ecosystem.
13. Rising sea levels and saltwater intrusion associated with climate change are threats that Kakadu National Park is experiencing.
    a. Suggest why these threats are associated with climate change.
    b. Suggest effects that these new threats may have on the (i) biotic and (ii) abiotic parts of this ecosystem.
    c. Suggest actions that could be taken to reduce the loss of biodiversity within Kakadu National Park.
14. Global warming and climate change is a current issue that is not going away.
    a. Outline the most accepted view within the scientific community of the cause of global warming.
    b. Describe examples of effects or consequences of global warming that have been suggested by scientists.
    c. State your opinion about the possible (i) cause, (ii) effects and (iii) solutions for global warming.
    d. View the top ten arguments about global warming that are used by sceptics. Rank these statements in order of most like your opinion to least like your opinion. Justify your ranking.
    e. State the difference between an opinion, a theory and a fact.
    f. Can scientists have opinions? If you agree, when, how and why should these be shared? If you do not agree, why not?
    g. Should science play a part in the making of climate policy? Justify your response.
    h. Suggest possible reasons for the climate debate.
15. Agriculture has had (and continues to have) a devastating effect on a number of marine ecosystems. Hypoxia in coastal zones from nitrogen and phosphorus outputs of agricultural and livestock industries is one such example.
    a. Using your knowledge of the nitrogen and phosphorus cycles, explain how these outputs may damage marine ecosystems.
    b. Suggest strategies that may reduce the negative impact that agriculture has on our ecosystems.

Fully worked solutions and sample responses are available in your digital formats.

on Resources

eWorkbook Reflection (ewbk-3038)

teachon

Test maker

Create customised assessments from our extensive range of questions, including teacher-quarantined questions. Access the assignments section in learnON to begin creating and assigning assessments to students.

RESOURCE SUMMARY

on Resources

Below is a full list of **rich resources** available online for this topic. These resources are designed to bring ideas to life, to promote deep and lasting learning and to support the different learning needs of each individual.

7.1 Overview

eWorkbooks
- Topic 7 eWorkbook (ewbk-4828)
- Starter activity (ewbk-4830)
- Student learning matrix (ewbk-4832)

Video eLessons
- Climate change protests (eles-4175)
- Asteroid impact (eles-2730)

Practical investigation eLogbook
- Topic 7 Practical investigation eLogbook (elog-0566)

7.2 Global systems

eWorkbooks
- Recycling carbon (ewbk-4841)
- Cycles in nature (ewbk-4843)
- Labelling the water cycle (ewbk-4833)
- Labelling the carbon cycle (ewbk-4835)
- Labelling the nitrogen cycle (ewbk-4837)
- Labelling the phosphorus cycle (ewbk-4839)

Video eLessons
- The water cycle (eles-0062)
- Removing algae from a waterway (eles-2731)
- Excessive clearing and deforestation (eles-2905)

Interactivities
- Labelling the water cycle (int-8100)
- The different biomes on Earth (int-8228)
- Labelling the carbon cycle (int-8101)
- Labelling the nitrogen cycle (int-8102)
- Labelling the phosphorus cycle (int-8103)
- Lake Urmia in 1998 and in 2011 (int-5605)

Practical investigation eLogbooks
- Investigation 7.1: Effect of deforestation (elog-0568)
- Investigation 7.2: Effect of acid rain on plants (elog-0570)

Weblinks
- Australian State of the Environment: Land clearing
- WWF Footprint Calculator

7.3 Climate patterns

Video eLesson
- Weather station (eles-2733)

Interactivities
- Surface energy distribution (int-5882)
- Wind patterns (int-5883)

Practical investigation eLogbook
- Investigation 7.3: Exploring the axis tilt of the Earth (elog-0572)

7.4 Climate change

eWorkbooks
- Ozone layer (ewbk-4847)
- Global warming and the greenhouse effect (ewbk-4851)
- Secrets in the ice (ewbk-4849)

Video eLessons
- Ozone is produced by smog (eles-2907)
- Analysing core samples (eles-4176)
- Global warming in Australia (eles-0057)
- Air temperature over the Earth (eles-2732)

Interactivities
- Sources of greenhouse gases (int-5884)
- Secrets in the ice (int-5885)

Weblinks
- 2018 Sustainable Cities Index
- 2010 Sustainable Cities Index

7.5 Biodiversity and climate change

eWorkbook
- How climate change impacts biodiversity (ewbk-4853)

Video eLesson
- Polar bears (eles-2908)

Interactivities
- Changing climate indicators (int-5886)

Practical investigation eLogbook
- Investigation 7.4: Investigating rising ocean levels (elog-0574)

Weblinks
- Ongoing loss of biodiversity in amphibians
- Risk of extinction to amphibians

7.6 Cool solutions

eWorkbooks
- Slowing global warming (ewbk-4855)
- A dome away from home (ewbk-4857)

Video eLesson
- Biosphere 2, southern Arizona (eles-2912)

Interactivities
- The survival game (int-0217)
- Water conservation within the Biosphere 2 wilderness environment (int-5890)

Practical investigation eLogbook
- Investigation 7.5: How much oxygen is produced in a closed system? (elog-0576)

Weblinks
- United Nations climate change parties
- Biosphere 2

7.8 Project — Fifty years later

ProjectsPLUS

- The fifty years after (pro-0115)

7.9 Review

Digital document

- Key terms glossary (doc-34941)

eWorkbooks

- Topic review Level 1 (ewbk-4859)
- Topic review Level 2 (ewbk-4861)
- Topic review Level 3 (ewbk-4863)
- Study checklist (ewbk-4865)
- Literacy builder (ewbk-4866)
- Crossword (ewbk-4868)
- Word search (ewbk-4870)
- Reflection (ewbk-3038)

Practical investigation eLogbook

- Topic 7 Practical investigation eLogbook (elog-0566)

To access these online resources, log on to **www.jacplus.com.au**.

8 Forces, energy and motion

LEARNING SEQUENCE

8.1 Overview 520
8.2 Average speed, distance and time 522
8.3 Measuring speed 530
8.4 Acceleration and changes in velocity 536
8.5 Forces and Newton's First Law of Motion 541
8.6 Newton's Second Law of Motion 549
8.7 Newton's Third Law of Motion 552
8.8 Work and energy 556
8.9 Conservation of energy 561
8.10 Designing safety devices 567
8.11 Thinking tools — Cycle maps 572
8.12 Project — Rock and rollercoaster 574
8.13 Review 575

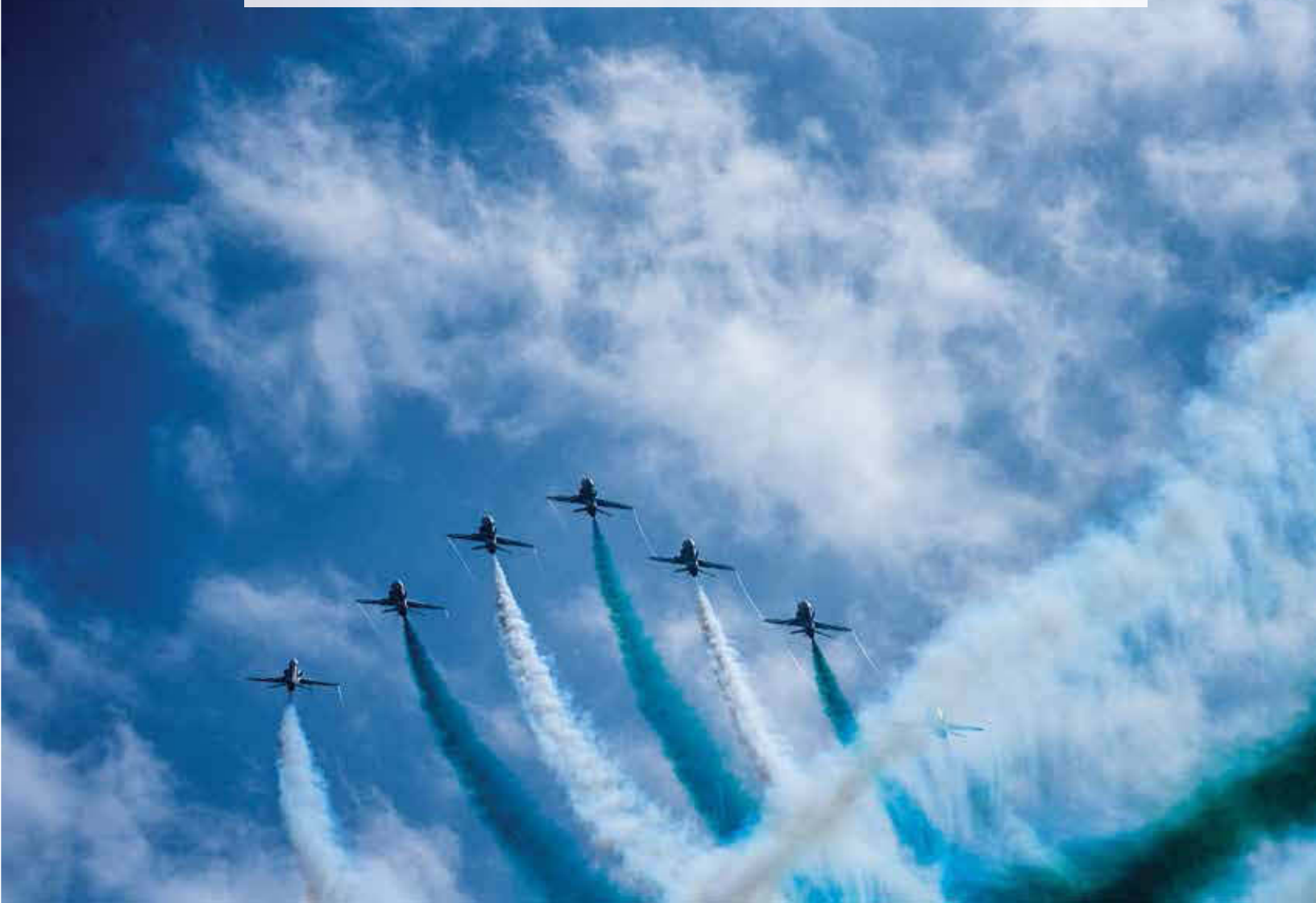

8.1 Overview

Numerous **videos** and **interactivities** are embedded just where you need them, at the point of learning, in your learnON title at www.jacplus.com.au. They will help you to learn the content and concepts covered in this topic.

8.1.1 Introduction

The thrill of a rollercoaster ride allows you to experience sudden changes in motion. When the car suddenly falls, you seem to get left behind just for a moment. When you reach the bottom of the track and the car rises, your stomach seems to sink. And when you round a bend, your body seems to be flung sideways. Such a ride raises many questions about the way in which forces affect motion and energy.

The laws of motion discussed in this topic were established centuries ago, yet are still vital for workers in many fields. They form the basis of calculations that allow for the construction of vehicles, precision sports measurements and safe theme park rides. Any further study of physics will require a thorough understanding of this topic.

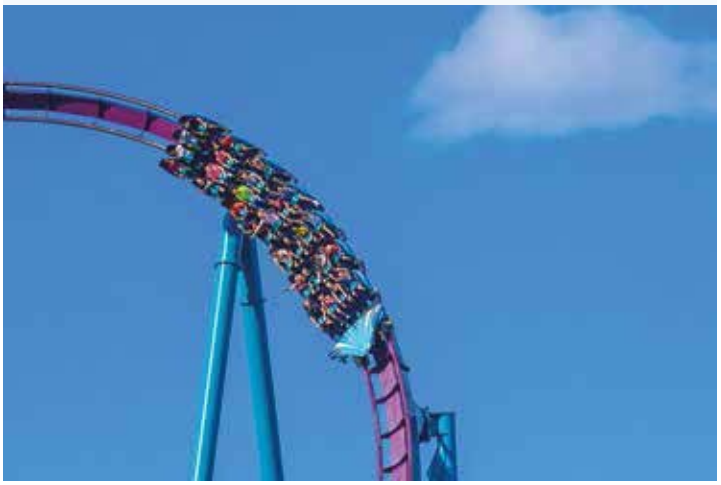

FIGURE 8.1 The design of rollercoasters requires an understanding of forces, energy and motion.

on Resources

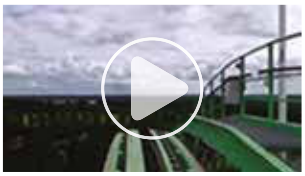

Video eLesson The fastest and most popular rollercoaster in the Netherlands (eles-2734)

Watch this video to watch the motion of a rollercoaster. The rollercoaster shown is the fastest and most popular rollercoaster in the Netherlands.

8.1.2 Think about forces, energy and motion

1. Could a kangaroo win the Melbourne Cup?
2. How do radar guns measure the speed of cars?
3. Why do you feel pushed to the left when the bus you are in turns right?
4. Why do space rockets seem to take forever to get off the ground?
5. Why does it hurt when you catch a fast-moving ball with your bare hands?
6. What does doing work really mean?
7. Why can't a tennis ball bounce higher than the height from which it is dropped?
8. Why are cars deliberately designed to crumple in a crash?

8.1.3 Science inquiry

A world of forces, energy and motion

Find out what you already know about forces, energy and motion by answering the following questions.

1. Use a small toy car or a motorised car. Model each of the following motions, and then describe the movement a passenger in a car would feel when it:
   a. accelerates suddenly
   b. stops suddenly
   c. takes a sharp left turn.
2.

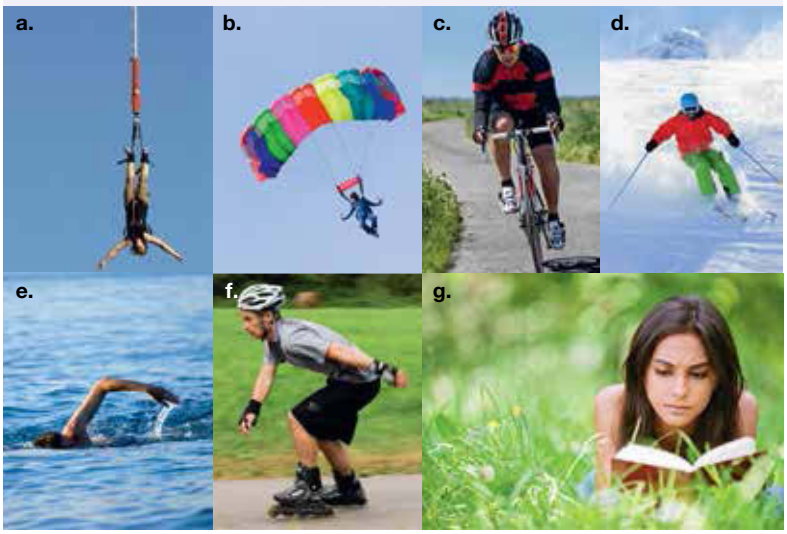

FIGURE 8.2 What forces are acting on the different people?

Copy and complete the following table to list the forces acting on each of the people shown in the photos in figure 8.2. The number of forces acting on each of them is provided in brackets.

TABLE Forces acting on people in different situations

Person	Forces acting on the person
a. Bungee jumper (3)	
b. Parachutist (3)	
c. Cyclist (5)	
d. Skier (2)	
e. Swimmer (4)	
f. Skater (5)	
g. Reader (2)	

3. Some of the people in the photographs in figure 8.2 are accelerating (speeding up); others may be travelling at a steady speed or slowing down.
   a. Which three of the people are the most likely to be accelerating? How do you know?
   b. Which three people are most likely to be moving at a non-zero constant speed? How do you know?
   c. Which three people are clearly losing gravitational potential energy?

   According to the Law of Conservation of Energy, energy cannot be created or destroyed. It can only be transformed into another form of energy or transferred to another object.
   d. What happens to the lost gravitational potential energy of each of the three people referred to in part (b)? What happens if they reach a steady speed?
4. Use a plastic or paper bag (or other appropriate material) and string to create a parachute. Attach a small mass at the end to represent the person. Carefully drop the parachute.
   a. Were you able to observe all the forces you listed in question 2.
   b. Which forces would be classed as non-contact forces? How do you know?
   c. Compare dropping your parachute inside to dropping it outside. What differences do you notice in the movement of a parachute and the forces acting on it?
   d. Add more mass to the bottom of your parachute. What do you notice? Does this change the forces acting on the parachute?

on Resources

eWorkbook	Topic 8 eWorkbook (ewbk-6456) Student learning matrix (ewbk-6460) Starter activity (ewbk-6458)
Practical investigation eLogbook	Topic 8 Practical investigation eLogbook (elog-0705)
learnon	Access and answer an online Pre-test and receive **immediate corrective feedback** and **fully worked solutions** for all questions.

8.2 Average speed, distance and time

LEARNING INTENTION

At the end of this subtopic you will be able to explain the meaning of average speed and be able to use the average speed formula to calculate speed, distance or time. You will also be able to describe the vector quantities of displacement and velocity.

8.2.1 Calculating speed

Speed is a measure of the **rate** at which an object moves over a distance. In other words, it tells you how quickly distance is covered. We use v to represent speed. We sometimes use the word **velocity**, $\boldsymbol{v}$, to mean the same as speed. Speed and velocity are different (as discussed in section 8.2.4) but for now we will consider the two words interchangeable.

Imagine you are in a car travelling at 110 kilometres per hour (km/h). This means that if this speed were maintained, the car would travel 110 kilometres every hour.

In two hours, the car would be expected to travel 220 kilometres. A journey over that distance is unlikely to be completed at a constant speed. Speed is usually measured in kilometres per hour, km/h, or metres per second, m/s.

DISCUSSION

List some reasons why the speed of the car might need to vary from the fixed speed of 110 km/h.

If your friend asked how fast you travelled on a journey where your actual speed was constantly changing, then without presenting them with a graph showing changing speeds over time, the best that you can do is to describe your **average speed**.

Average speed (represented by v_{av}) is based on how far you travelled in the total time of your journey. It does not take into account the fluctuations in speed that occurred through the journey. It can be calculated by dividing the total distance travelled by the total time taken.

Average speed

$$\text{average speed} = \frac{\text{total distance travelled}}{\text{total time taken}}$$

In symbols, this formula is usually expressed as:

$$v_{av} = \frac{d}{t}$$

Where v_{av} is the average speed
d is the total distance travelled
t is the total time taken.

speed a measure of the rate at which an object moves over a distance

rate how a physical quantity changes with respect to time

velocity a measure of rate of change in position, with respect to time, described by a magnitude and direction

average speed total distance travelled divided by time taken

Example 1: Calculating average speed in m/s

A cheetah sprints after a young impala, covering the 150-metre distance between them in 6 seconds. To calculate the average speed of the cheetah, use the average speed equation.

$$\begin{aligned}\text{average speed} &= \frac{\text{total distance travelled}}{\text{total time taken}}\\ &= \frac{150\ \text{m}}{6\ \text{s}}\\ &= 25\ \text{m/s (approximately 90 km/h)}\end{aligned}$$

Example 2: Calculating speed in cm/min

The average speed of a snail that takes 10 minutes to cross an 80-centimetre concrete paving stone in a straight line is:

$$\begin{aligned}v_{\text{av}} &= \frac{d}{t}\\ &= \frac{80\ \text{cm}}{10\ \text{min}}\\ &= 8\ \text{cm/min}\end{aligned}$$

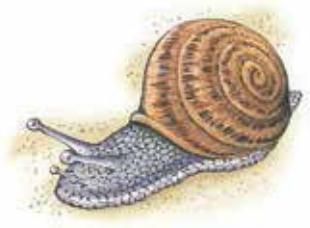

FIGURE 8.3 The average speed of a snail is often calculated in cm/min.

8.2.2 Converting between units of speed

The speed of a vehicle is usually expressed in kilometres per hour (km/h). However, sometimes it is more convenient to express speed in different units. Speed must, however, always be expressed as a unit of distance divided by a unit of time.

The easy way to do this is to use the units in the equation.

If distance is in kilometres and time is in hours then:

$$\frac{\text{km}}{\text{h}} = \text{km/h (or km h}^{-1}\text{)}$$

For slower speeds, smaller units may be used. If distance is in metres and time is in seconds then:

$$\frac{\text{m}}{\text{s}} = \text{m/s (or m s}^{-1}\text{)}$$

The speed at which grass grows could sensibly use units where distance is in millimetres and time is in weeks. In this case:

$$\frac{\text{mm}}{\text{week}} = \text{mm/week (or mm week}^{-1}\text{)}$$

When converting into different units, you may:

1. Convert the distance and time into the correct units first and then calculate the average speed.
2. Use a conversion (refer to the following pink box) to convert between units of speed.

Converting between km/h and m/s

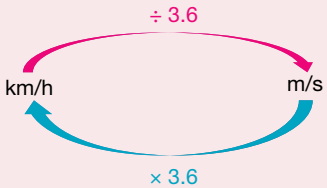

Example 3:

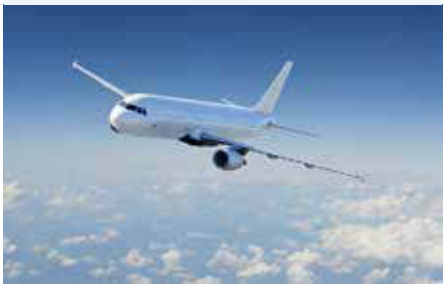

FIGURE 8.4 Though aeroplanes change speed throughout a journey, the distance and time can be used to calculate the average speed.

Calculating average speed in km/h and m/s

The average speed of an aeroplane that travels from Perth to Melbourne, a distance of 2730 kilometres by air, in 3 hours is:

$$\begin{aligned} v_{av} &= \frac{d}{t} \\ &= \frac{2730 \text{ km}}{3 \text{ hours}} \\ &= 910 \text{ km/h} \end{aligned}$$

The average speed formula can also be used to express the speed in metres per second (m/s) by converting kilometres to metres and hours to seconds. There are 1000 metres in 1 kilometre and 3600 seconds in 1 hour (60 s × 60 min).

$$\begin{aligned} v_{av} &= \frac{d}{t} \\ &= \frac{2730 \times 1000 \text{ m}}{3 \times 3600 \text{ s}} \text{ (converting kilometers to meters and hours to second)} \\ &= 253 \text{ m/s} \end{aligned}$$

ACTIVITY: Converting from m/s to km/h

Look back at example 1, which calculated the speed of the cheetah as 25 m/s. Convert this speed into km/h.

8.2.3 Calculating distance and time

The formula used to calculate speed (and, in turn, average speed) can also be used to calculate the distance travelled or the time taken by rearranging the equation to make distance or time the subject.

$$\text{For speed: } v = \frac{d}{t}$$

(Remember, this formula calculates *average speed*; however, we will use v instead of v_{av} for simplicity.)

If we know the speed we are travelling at and want to calculate the distance we would travel in a given time, assuming we maintain a constant speed, distance must become the subject of the equation. Multiplying both sides of the equation by t we obtain:

$$\begin{aligned} v \times t &= \frac{d}{t} \times t \\ v \times t &= \frac{d}{\cancel{t}} \times \cancel{t} \\ d &= vt \end{aligned}$$

If we know the distance to be travelled and an estimate for our average speed, we can calculate how long a journey should take by making time the subject of the equation. It is important to do this carefully, however, because a common mistake is to simply move the distance to the left side of the equation. Using the formula to calculate distance and dividing both sides by velocity gives:

$$\begin{aligned} \frac{d}{v} &= \frac{vt}{v} \\ \frac{d}{v} &= \frac{\cancel{v}t}{\cancel{v}} \\ t &= \frac{d}{v} \end{aligned}$$

Using a formula triangle

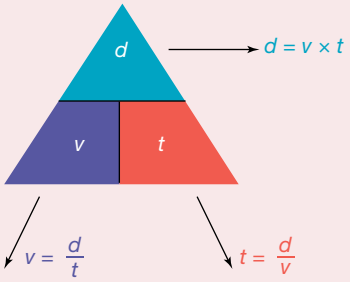

Sometimes rearranging these equations correctly can be difficult. It can be helpful to use a formula triangle to find the right equation.

To use the triangle, simply cover the value that you want to calculate and if the remaining values are next to each other, you multiply them. If they are above each other, you divide them.

Note: when using the speed formula to calculate distance or time, the units used for distance and time must be the same as those used in the unit for speed. If the units are not the same, you will need to convert them.

Example 4: Calculating distance when speed and time are known

The distance covered in two and a half hours by a train travelling at an average speed of 70 km/h is:

$$\begin{aligned} d &= vt \\ &= 70 \times 2.5 \\ &= 175 \text{ km} \end{aligned}$$

Example 5:

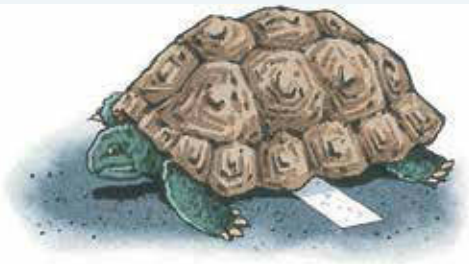

FIGURE 8.5 The time taken for a tortoise to cross a highway requires knowing both the distance and speed.

Calculating time when distance and speed are known

The time taken for a giant tortoise to cross a 6-metre-wide deserted highway at an average speed of 5.5 cm/s is:

$$\begin{aligned} t &= \frac{d}{v} \\ &= \frac{6 \times 100 \text{ cm}}{5.5 \text{ cm/s}} \\ &= 109 \text{ s (to the nearest second)} \\ &= 1 \text{ min } 49 \text{ s} \end{aligned}$$

Note that a unit conversion was required for this question.

8.2.4 When the direction matters

Imagine you are a pilot. You are flying through such thick fog that you can see nothing at all through the windows. You are relying entirely on your instruments and instructions from flight control. You are nearly out of fuel and must land. Over the radio you are told to approach the runway with a speed of 100 m/s. This information is useless to you because you don't know which way to fly at that speed. A more useful piece of information would be to fly at a velocity of 100 m/s in an easterly direction. This would at least point you at the right runway!

As covered earlier in this subtopic, velocity and speed can sometimes be used to mean the same thing. This is only true if you are not concerned with the direction you are travelling in. The distinction between speed and velocity can be summed up as:

- Speed is a measure of the rate at which distance is covered. It has a size or **magnitude** only and is described as a **scalar quantity** because it only has 'scale' or size information. Direction doesn't matter.
- Velocity is actually a measure of the rate of change in **position**. To describe a change in position, the direction must be stated. Velocity has a direction as well as a magnitude (size) and is known as a **vector quantity**. The vector version of distance — that is, the distance moved in a certain direction — is known as **displacement**.

magnitude size

scalar quantity any quantity that is described by a magnitude, but no direction

position the location of an object

vector quantity any quantity that is described by both magnitude and direction

displacement the change in position of an object (from the start to end position)

Writing vectors

When writing vectors, we often show the variable in bold, or with a right facing arrow above the variable (for example, $\boldsymbol{v}$ or $\vec{v}$).

This representation is used with all vector quantites, where the variable is either bolded or has a right facing arrow. Scalar quantities are never in bold.

8.2.5 Displacement, distance, velocity and speed

As mentioned in the previous section, displacement and velocity are both vector quantities, and therefore are described by both a magnitude and direction.

Displacement is the change in position of an object. *Note*: the symbol $\boldsymbol{s}$ can also be used to represent displacement.

Displacement of an object

The displacement of an object that has move from position x_1 to position x_2 can be expressed as:

$$\begin{aligned}\text{displacement} &= \text{change in position}\\ &= \text{final position} - \text{initial position}\\ \Delta\boldsymbol{x} &= \boldsymbol{x}_2 - \boldsymbol{x}_1\end{aligned}$$

Where $\Delta\boldsymbol{x}$ is the change in position
$\boldsymbol{x}_1$ is the initial position
$\boldsymbol{x}_2$ is the final position.

The triangle-shaped symbol, Δ, is used to represent the change in a quantity; this symbol (taken from the Greek alphabet) is called delta.

Velocity is the change in position over time.

Velocity of an object

$$\begin{aligned}\text{velocity} &= \frac{\text{displacement}}{\text{time taken}}\\ &= \frac{\Delta\boldsymbol{x}}{t}\\ \boldsymbol{v} &= \frac{\boldsymbol{x}_2 - \boldsymbol{x}_1}{t}\end{aligned}$$

Where $\boldsymbol{v}$ is the velocity
$\Delta\boldsymbol{x}$ is the displacement
t is the time taken

At a snail's pace

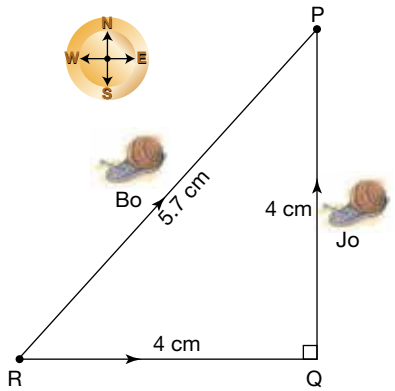

FIGURE 8.6 Calculating displacement, distance, speed and velocity depends on both magnitude and direction.

Imagine a race between two snails, Bo and Jo, between the points P and R, as shown in figure 8.6. Bo, being slower but smarter, takes the direct route. Jo, faster but not as clever, takes an indirect route via Q and travels a greater distance. The race is a dead heat — both snails finish in one minute.

Table 8.1 describes the motion of the two snails and shows the difference between their speed and velocity.

Notice that with no change in direction (as for Bo), the magnitude of the velocity is the same as the speed. If direction changes, velocity and speed will be different (as for Jo).

TABLE 8.1 The race between Bo and Jo

	Bo	Jo
Average speed	$\frac{\text{Distance travelled}}{\text{time taken}}$ $= \frac{d}{t}$ $= \frac{5.7\text{ cm}}{1\text{ min}}$ $= 5.7\text{ cm/min}$	$\frac{\text{Distance travelled}}{\text{time taken}}$ $= \frac{d}{t}$ $= \frac{8.0\text{ cm}}{1\text{ min}}$ $= 8.0\text{ cm/min}$
Average velocity	$\frac{\text{Change in position}}{\text{time taken}}$ $= \frac{\Delta \mathbf{x}}{t}$ $= \frac{5.7\text{ cm NE}}{1\text{ min}}$ $= 5.7\text{ cm/min NE}$	$\frac{\text{Change in position}}{\text{time taken}}$ $= \frac{\Delta \mathbf{x}}{t}$ $= \frac{5.7\text{ cm NE}}{1\text{ min}}$ $= 5.7\text{ cm/min NE}$

The sign and direction convention to determine the direction of a vector quantity

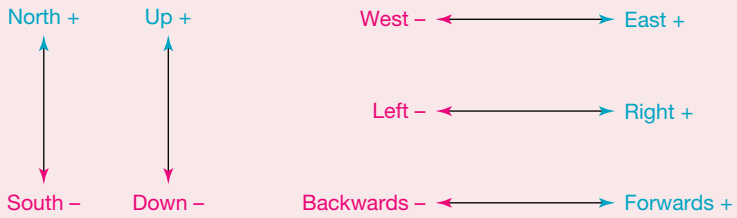

When dealing with motion in a straight line, it is important to define which direction will be represented by positive numbers and which direction will be represented by negative numbers. Common conventions are:

8.2.6 Using position-time and velocity-time graphs

Position-time graphs

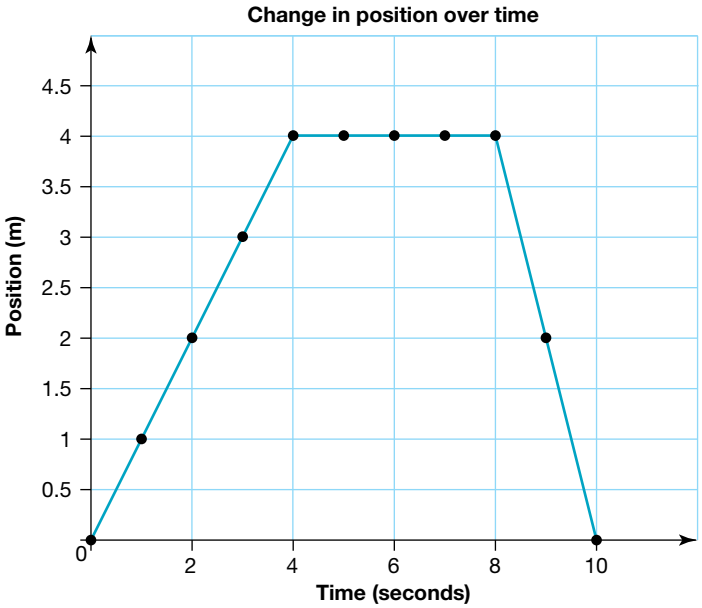

FIGURE 8.7 A position-time graph

The movement of an object over a time period can be observed using position-time graphs. An example of this can be seen in figure 8.7. These also allow for the speed and velocity to be determined.

For example, if figure 8.7 shows the journey of a person, we can determine the following.

- They travelled four metres in the first four seconds.
- They did not move (had a speed of 0 m/s) between 4 and 8 seconds.
- At 8 seconds, they turned around and went back to the same position they started in.

- They travelled at a faster speed between 8 and 10 seconds than they did between 0 and 4 seconds: between 0 and 4 seconds, they travelled 4 metres in 4 seconds (a speed of 1 m/s) whereas between 8 and 10 seconds, they travelled 4 metres in 2 seconds (a speed of 2 m/s). A steeper slope represents a faster speed.
- They had a negative velocity between 8 and 10 seconds. This is because the displacement is negative (–4 m), therefore their velocity must be –2 m/s (or 2 m/s in the opposite direction).

Velocity-time graphs

The velocity-time graph is a similar type of graph to the position-time graph. Velocity-time graphs also provide information about the movement of an object over a period of time. These can be created from position-time graphs, or through using other data on velocity.

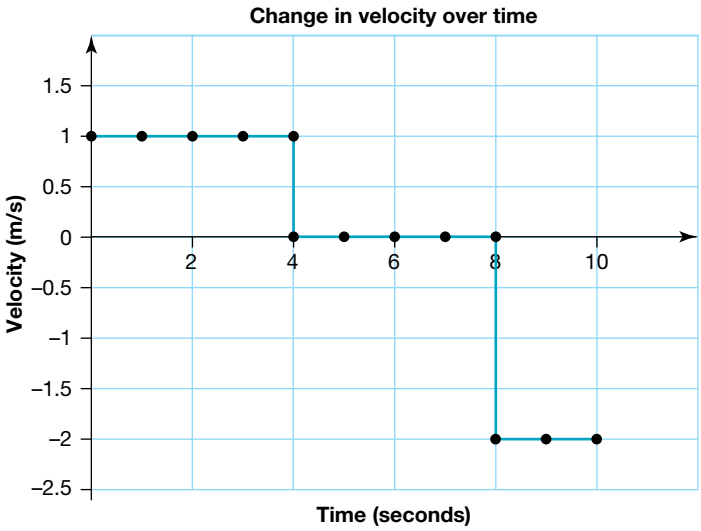

FIGURE 8.8 A velocity-time graph

The graph shown in figure 8.8 was created using the data in figure 8.7.

- The velocity between 0 and 4 seconds was 1 m/s.
- The velocity between 4 and 8 seconds was 0 m/s (the person was not moving).
- The velocity between 8 and 10 seconds was –2 m/s (the person was moving in the opposite direction).

on Resources

eWorkbook Speed and velocity (ewbk-6474)

Weblink Adding vectors

assesson Additional automatically marked question sets

8.2 Exercise

learnon

To answer questions online and to receive **immediate feedback** and **sample responses** for every question, go to your learnON title at www.jacplus.com.au.

Select your pathway

LEVEL 1	LEVEL 2	LEVEL 3
Questions 1, 3, 5, 7	Questions 2, 6, 9, 11	Questions 4, 8, 10, 12

Remember and understand

1. Explain the difference between scalar and vector quantities and give one example of each.
2. Classify each of the following quantities as either a scalar or a vector.
   a. Mass b. Force c. Speed d. Distance
   e. Displacement f. Temperature g. Acceleration h. Density
3. Explain the difference between speed and velocity. Use an example to support your explanation.

Apply and analyse

4. Determine the average speed of each of the following.
   a. A racehorse that wins the 3200 m Melbourne Cup in a time of 3 min 20 s (in m/s).
   b. A kangaroo fleeing from a dingo, which bounds a distance of 2.5 km in 3 min (in m/s).
   c. A dolphin that just manages to keep up with a speeding boat for a distance of 2 km over a period of 3 min (in km/h).
   d. A sea turtle that is able to maintain its maximum speed for 0.5 h and in that time swims a distance of 16 km (in km/h).
   e. An Olympic swimmer who completes a 1500 m training swim in 16 min (in km/h).
   f. A mosquito that flies a distance of 2 m in 4 s (in cm/s).
5. John travels 400 km north but then backtracks south for 150 km to pick up a friend. What is John's total displacement?
6. Calculate how long it would take you to walk from Melbourne to Sydney, a distance of 900 km, if you walked at an average speed of the following.
   a. 5 km/h without stopping
   b. 5 km/h for 10 h each day
   c. 1.5 m/s without stopping
7. Calculate how far a snail can crawl if it moves at an average speed of 8.0 cm/min for the following.
   a. 3 minutes
   b. 3 hours
8. In a heat of a swimming trial, a swimmer swims the 100 m breaststroke event in 68 s. The event is completed in a pool that is 50 m long. She finishes the event at the same end of the pool from which she started. If she begins the event by swimming due north, and takes 35 s to swim the first 50 m, calculate the following.
   a. Her average speed for the whole swim
   b. Her average velocity for the first 50 m
   c. Her average velocity for the whole swim
9. A swimmer completes a 1500 m race in 870 s. Calculate the swimmer's average speed in the following units.
   a. m/s
   b. km/h
10. A 200 m race is held on a circular track, 400 m in circumference. The race starts on the east side of the track and finishes on the west side. The winner finishes in 23 seconds. Calculate the following.
    a. The average speed of the winner
    b. The average velocity of the winner
    c. The displacement and velocity of a runner who completed the whole 400 m in 50 seconds.

Evaluate and create

11. SIS
    a. Design a chart with pictures that compares the speeds of a range of animals.
    b. Calculate the distance each animal can run in 8 minutes (assuming they can maintain the same speed) and show this data on a bar graph.
12. SIS A film crew are making a documentary about Australian wildlife. They want to carry out a measurement of the typical speeds that the creatures travel at. Considering the equipment likely to be at their disposal, design an experiment to gather these measurements. State the equipment used, measurements to be made and calculations that would need to be carried out.

Fully worked solutions and sample responses are available in your digital formats.

8.3 Measuring speed

LEARNING INTENTION

At the end of this subtopic you will be able to describe how speed is measured with the help of different devices and the importance of controlling speed on the roads for safety.

8.3.1 Keeping track of the speed

When British Formula One racing driver Lewis Hamilton broke the Australian Grand Prix qualifying lap record in 2019, he completed a 5.303 km lap in 80.486 seconds.

His average speed was:

$$v_{av} = \frac{d}{t}$$
$$= \frac{5303 \text{ m}}{80.486 \text{ s}}$$
$$= 65.89 \text{ m/s about } 237 \text{ km/h.}$$

However, he was able to speed down the straight at speeds of up to 320 km/h.

Clearly, the average speed does not provide much information about the speed at any particular instant during the race.

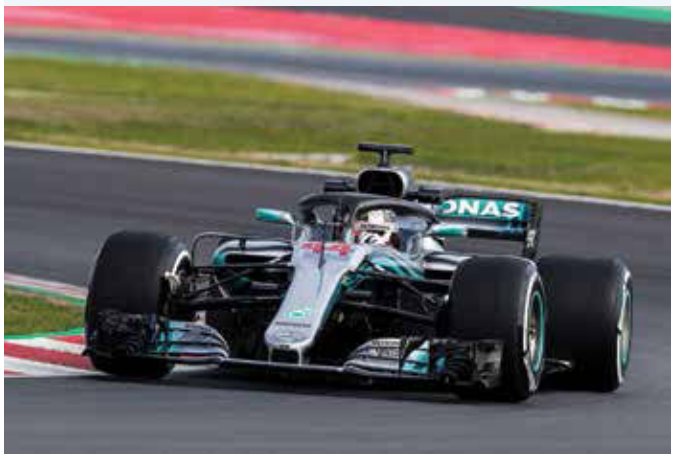

FIGURE 8.9 The average speed and instantaneous speed of a car racing in the Grand Prix varies.

The full story of Lewis Hamilton's qualifying lap could be more accurately told if his average speed was measured over many short intervals throughout the event. For example, if stopwatches were placed at every 100-metre point along the track, his average speed for each 100-metre section of the circuit could then be calculated. If stopwatches were placed every metre along the track, his average speed for each 1-metre section could be calculated. By using more stopwatches and placing them closer together, a more accurate estimate of his **instantaneous speed** can be obtained. The instantaneous speed is the speed at any particular instant of time.

instantaneous speed speed at any particular instant of time

8.3.2 Measuring speed: Ticker timers

If a car were to drip oil on the road, with one drop landing every second, this information could be used to find the speed of the car. If a big puddle formed under the car, then the car must be stationary. If the drops are 10 metres apart, the car must be travelling at 10 m/s. If the drops get further apart, the car must be accelerating.

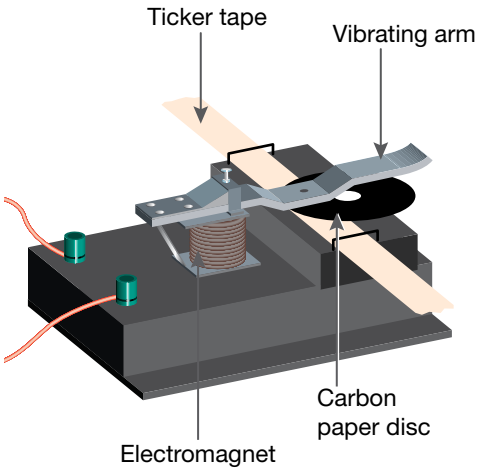

FIGURE 8.10 Motion can be recorded with a ticker timer.

Rather than dripping oil, a ticker timer provides a simple way of recording motion in a laboratory. When the ticker timer is connected to an AC power supply, its vibrating arm strikes its base 50 times every second. Paper ticker tape attached to a moving object is pulled through the timer. A disc of carbon paper between the paper tape and the vibrating arm ensures that a black dot is left on the paper 50 times every second; that is, a black dot is made every fiftieth of a second.

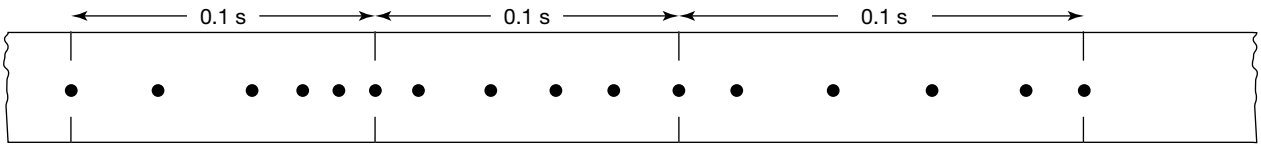

FIGURE 8.11 Each marked interval represents a time of 0.1 s.

The average speed between each pair of dots is determined by dividing the distance between them by the time interval. To make calculating the speed easier, every fifth dot can be marked, as shown in figure 8.11. Each marked interval on the tape represents five-fiftieths of a second — that is, 0.1 seconds.

The distance between the first and last dot within the first interval is 4.2 cm. The average speed during the first interval on the tape shown is:

$$v_{av} = \frac{4.3 \text{ cm}}{0.1 \text{ s}}$$
$$= 43 \text{ cm/s}.$$

EXTENSION: Measuring nautical speed

A common nautical measurement of speed is the knot. This dates from the 17th century, when sailors measured the speed of their ship by using something called a 'common log'. This was a coil of rope with regularly spaced knots, attached to a piece of wood. By using a sand timer and counting the number of knots that passed through his fingers, a sailor could get an estimate of the speed of the ship. One knot is approximately equivalent to 1.85 km/h.

8.3.3 Measuring speed: Motion detectors

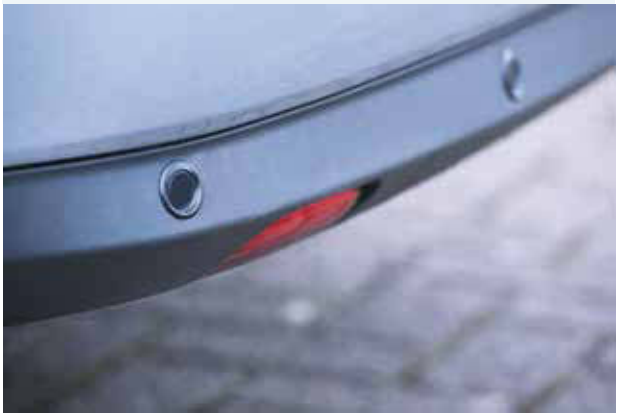

FIGURE 8.12 Sonic motion detectors are used on the bumpers of cars to help the driver detect the distance between the car and another object.

In many classrooms, ticker timers have been replaced with **sonic motion detectors**. These devices send out pulses of ultrasound at a frequency of about 40 kHz (kilohertz is used to measure frequency and is equal to 1000 cycles per second) and detect the reflected pulses from the moving object. The device uses the time taken for the pulses to return to calculate the distance between itself and the object. A small computer in the motion detector calculates the speed of the object.

A light beam can be used as a switch. When a light detector stops detecting light, the beam must have been cut. This triggers an alarm. The same technology can be used to measure speed.

At the PyeongChang Winter Olympics, sensor systems were used for the first time to provide continuous measurements from the start to the finish of events, meaning that athletes could gain an immediate understanding of where they gained or lost time, or where they won or lost points. Additionally, this information meant that people in the venues, as well as those at home watching on television, could have a far greater understanding of each sport as it happened.

This technology can also be found in **light gates**. When an object passes through the 'gate' where the beam is, a detector in the gate can no longer sense the light, so triggers a timer. When the object leaves the gate, the beam is now detected so the timer stops. By knowing the length of the object (usually a piece of card attached to a trolley) and the length of time as recorded by the gate, the speed of the object can be calculated.

sonic motion detector device that sends out pulses of ultrasound at a frequency of about 40 kHz and then detects the reflected pulses from the moving object

light gates gates used to measure the speed of an object using a timer and a detector

8.3.4 Measuring speed: Speedometers

The speedometer inside a vehicle has a pointer that rotates further to the right as the wheels of the vehicle turn faster. It provides a measure of the instantaneous speed.

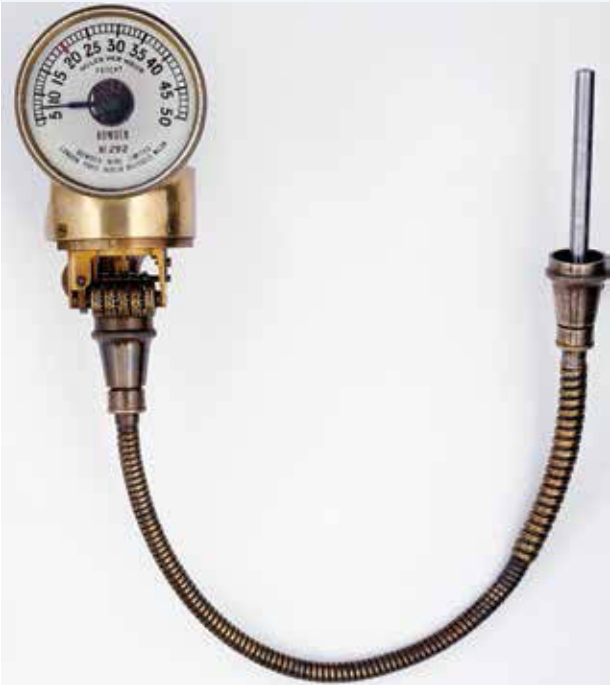

FIGURE 8.13 An older speedometer with a rotating magnet to help detect speed

Older speedometers use a rotating magnet that rotates at the same rate as the car's wheels. This is shown in figure 8.13. The rotating magnet creates an electric current in a device connected to the base of the pointer. As the car's speed increases, the magnet rotates faster, the electric current increases and the pointer rotates further to the right. You may have fitted a speedometer to your bicycle that also works in this way.

Newer electronic speedometers use a rotating toothed wheel that interrupts a stationary **magnetic field**. An electronic sensor detects the interruptions and sends a series of pulses to a computer, which calculates the speed using the **frequency** of the pulses.

Car speedometers are not 100 per cent accurate. In Australia, an error of up to 10 per cent is common. Speedometers are manufactured according to the diameter of the tyres on the vehicle. Any change in that diameter will make the reading on the speedometer inaccurate. This is why many people are caught speeding when they may think that their speed is legal.

8.3.5 Measuring speed: GPS

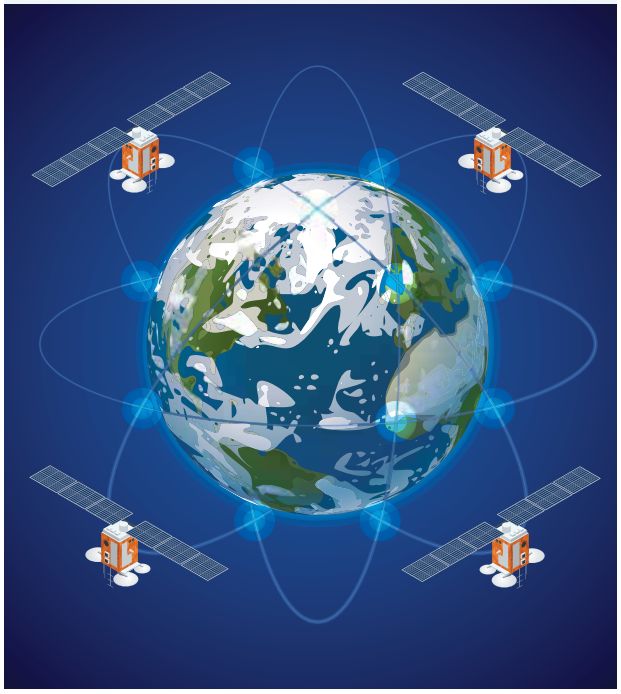

FIGURE 8.14 GPS works using numerous satellites orbiting the Earth

Many people rely on their satellite navigation system to give a more accurate measure of their speed. The **global positioning system (GPS)** uses radio signals from at least four of up to 32 satellites orbiting the Earth to accurately map your position (refer to figure 8.14), whether you are in a vehicle or on foot. GPS navigation devices usually calculate speed about once every second. To do this they measure the small perceived change in frequency of the received radio waves due to your motion relative to them. This is called the **Doppler effect**.

magnetic field area where a magnetic force is experienced

frequency the number of waves or pulses passing a single location in one second

global positioning system (GPS) device that uses radio signals from satellites orbiting the Earth to accurately map the position of a vehicle or individual

Doppler effect observed change in frequency of a wave when the wave source and observer are moving in relation to each other

SCIENCE AS A HUMAN ENDEAVOUR: The use of GPS locators in the AFL

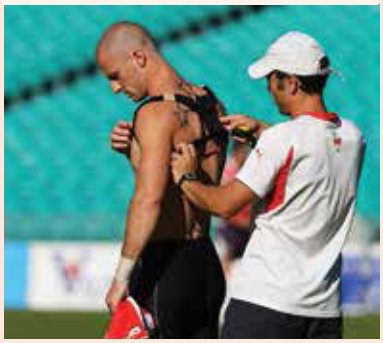

FIGURE 8.15 GPS used on AFL players

In the AFL, coaches and sports scientists use GPS locators to track the movement of players around the field. The locators are strapped to the player's upper back. A computer is used to analyse the data to provide information about distance covered, speed, time spent moving at different speeds, maximum speed and acceleration. A built-in sensor also monitors heart rate.

SCIENCE AS A HUMAN ENDEAVOUR: Speed and road safety

One of the major causes of road accidents and subsequent fatalities and injuries is excessive speed or driving at speeds that are unsafe for the road or weather conditions. Speed limits and speed advisories are set in an effort to minimise such accidents. The police use three different methods to monitor driving speeds as accurately as possible to ensure that speeding drivers are penalised.

FIGURE 8.16 Radar guns detect the speed of passing motorists.

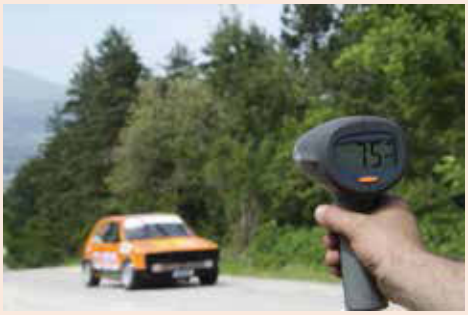

- Radar guns (shown in figure 8.16) and mobile radar units in police cars send out radio waves. The radio waves are reflected from the moving vehicle. However, the frequency of the waves is changed owing to the movement of the vehicle. The change in the frequency, called the Doppler effect, depends on the speed of the moving vehicle. The altered waves are detected by the radar gun or mobile unit, which calculates the instantaneous speed. One type of radar unit is linked to cameras that automatically photograph any vehicle that the radar detects as travelling above the speed limit.
- Police also use laser guns that send out pulses of light that are reflected by the target moving vehicle. The time taken for each pulse to return is recorded and compared with that of previous pulses. This allows the average speed over a very small time interval to be calculated. Laser guns are useful when traffic is heavy because they can target single vehicles with the narrow light beams. Radio waves (as used in radar guns) spread out and, in heavy traffic, it is difficult to tell which car reflected the waves.
- Digitectors consist of two cables laid across the road at a measured distance from each other. Each cable contains a small microphone that detects the sound of a moving vehicle as it crosses the cable. The measured time interval between the sounds is used to calculate the average speed of the vehicle between the cables. Although digitectors were phased out after the 1980s, they are regaining popularity as an alternative to radar and laser guns.

DISCUSSION

Why do you think digitectors are being used again? What advantages do you think they might have over radar guns and laser guns?

elog-0707

INVESTIGATION 8.1

Ticker timer tapes

Aim

To record and analyse motion using a ticker timer

Materials

- ticker timer
- G-clamp
- power supply
- ticker tape (in 60 cm lengths)
- scissors

Method

1. Clamp the ticker timer firmly to the edge of a table or bench so that you will be able to pull 60 cm of ticker tape through it.
2. Connect the ticker timer to the AC terminals of the power supply and set the voltage as instructed by your teacher (start with the lowest voltage first if unsure).
3. Thread one end of the ticker tape through the ticker timer so that it goes under the carbon paper disc.
4. Turn on the power supply and check that the ticker timer leaves a black mark on the ticker tape.
5. Hold the end of the ticker tape and walk away from the ticker timer so that the ticker tape moves through at a steady speed.
6. Remove the ticker tape and mark off the first clear dot made and every fifth dot after the first. (There should be four dots between each of the marked-off dots on the ticker tape.)

Results

1. Measure the distance travelled during each 0.1 s interval and write it on your tape. Label the intervals as interval 1, interval 2, interval 3, and so on.
2.

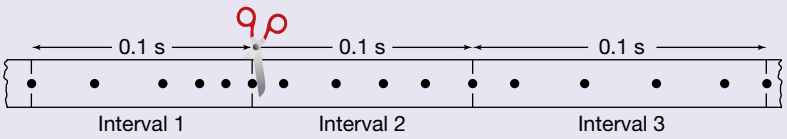

Cut your ticker tape into 0.1 s intervals.

3.

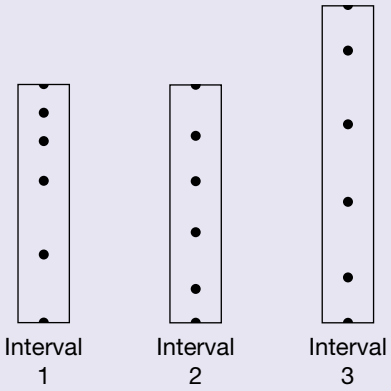

Glue the strips in order onto a sheet of paper as shown. Each strip shows the distance travelled during a 0.1 s time interval.

4. Use this to create a graph, showing how the speed changed with time.

Discussion

1. How much time elapsed between the printing of the first clear dot and the last dot marked off?
2. Calculate the average speed for the motion that took place between the printing of the first clear dot and the last marked dot.
3. Calculate the average speed during each 0.1 s interval.
4. Did you succeed in keeping your speed steady?
5. Suggest improvements in your investigations that would enable you to better keep a steady speed.

Conclusion

Write a clear conclusion for your investigation, outlining how ticker tape is used to determine speed, what speeds you calculated, and what your results showed about the consistency of your speed.

on Resources

eWorkbook	Ticker tapes (ewbk-6476)
Weblink	How do radar guns work?
assessON	Additional automatically marked question sets

8.3 Exercise

learnON

To answer questions online and to receive **immediate feedback** and **sample responses** for every question, go to your learnON title at www.jacplus.com.au.

Select your pathway

LEVEL 1	LEVEL 2	LEVEL 3
Questions	Questions	Questions
1, 2	3, 5	4, 6, 7

Remember and understand

1. Explain the difference between instantaneous speed and average speed. Use an example to support your explanation.
2. Which methods are used by the police to measure:
   a. average speed?
   b. instantaneous speed?
3. Explain the difference between digitectors, radar and laser guns.

Apply and analyse

4. Explain why a speedometer reading might not be accurate. Include anything that could change the diameter of the vehicle's tyres.
5. An experiment investigating motion was conducted. The first three intervals on the ticker tape measured 5.4 cm, 8.3 cm and 4.8 cm. Calculate the average speed during each of these 0.1 s intervals.
6. SIS Use data-logging equipment with a motion detector or light gates to record the motion of a toy car or cart down a slope. Use the software to produce a graph of distance versus time and a graph of speed versus time. Comment on the shape of your graphs.

Evaluate and create

7. SIS The following table shows data collected by students in a ticker-tape experiment where a trolley rolls down a gently sloping ramp. The total distance travelled after each dot is recorded. (At 50Hz there is a 20 ms time interval between dots.)

TABLE Data collected from a ticker tape of a trolley moving down a ramp

Time (ms)	Distance (mm)
20	1
40	4
60	9
80	16
100	25
120	36
140	50
160	67

a. Plot the distance travelled against time on a graph.
b. What does the shape of your graph tell you?
c. Calculate the average speed of the trolley between each pair of adjacent dots on the ticker tape.

Fully worked solutions and sample responses are available in your digital formats.

8.4 Acceleration and changes in velocity

LEARNING INTENTION

At the end of this subtopic you will be able to describe what acceleration is and calculate acceleration of an object that is speeding up or slowing down.

8.4.1 Getting faster

The accelerator pedal of a car is given that name because pushing down on it usually makes the car accelerate. When an object moves in a straight line, its **acceleration** is a measure of the rate at which it changes velocity.

acceleration rate of change in velocity

Average acceleration

The average acceleration can be calculated by dividing the change in velocity by the time taken for the change.

$$\text{average acceleration} = \frac{\text{change in velocity}}{\text{time taken}}$$

$$\boldsymbol{a}_{av} = \frac{\Delta \boldsymbol{v}}{t}$$

Where $\boldsymbol{a}_{av}$ is the acceleration (in m/s^2).

$\Delta \boldsymbol{v}$ is the change in velocity (in m/s). The change in velocity can be calculated as $\boldsymbol{v} - \boldsymbol{u}$, where $\boldsymbol{v}$ is the final velocity $\boldsymbol{u}$ is the initial velocity.

t is the time taken (in s).

Acceleration is often expressed in m/s/s (that is, metres per second per second) or m/s^2 (that is, metres per second squared). So, 10 m/s/s or 10 m/s^2 means 10 metres per second faster every second. However, sometimes other appropriate units may be used instead. When calculating acceleration, it is often useful to convert the units for velocity and time before placing them in the average acceleration fomula.

Example 6: Calculating average acceleration

A car travelling at 60 km/h increases its velocity to 100 km/h in 5.0 seconds. This is a positive change of +40 km/h. The car has an average acceleration of:

$$\begin{aligned}\text{average acceleration} &= \frac{\text{change in velocity}}{\text{time taken}}\\ &= \frac{\text{final velocity} - \text{initial velocity}}{\text{time taken}}\\ &= \frac{100\text{ km/h} - 60\text{ km/h}}{5.0\text{ s}}\\ &= \frac{40\text{ km/h}}{5.0\text{ s}} \text{ (convert 40 km/h to m/s by dividing 40 km/h by 3.6)}\\ &= \frac{11.1\text{ m/s}}{5.0\text{ s}}\\ &= 2.2\text{ m/s}^2\end{aligned}$$

That is, on average, the car increases its velocity by 2.2 m/s each second (2.2 m/s^2).

8.4.2 Slowing down

In straight line motion, if the acceleration of an object is in the opposite direction to its velocity, it is referred to as **deceleration**. Deceleration results in a reduction of speed.

Example 7: Calculating deceleration

A truck is travelling at 35 m/s at the bottom of a hill but 10 seconds later at the top of the hill it has a velocity of 15 m/s. The truck has an acceleration of:

$$\begin{aligned}\text{average acceleration} &= \frac{\text{change in velocity}}{\text{time taken}}\\ &= \frac{\text{final velocity} - \text{initial velocity}}{\text{time taken}}\\ &= \frac{15 - 35}{10}\\ &= \frac{-20}{10}\\ &= -2.0\text{ m/s}^2\end{aligned}$$

That is, on average, the truck decreases its velocity by 2 m/s each second, because its acceleration is in the opposite direction to its velocity.

deceleration a decrease in speed or velocity, where acceleration is in the opposite direction to velocity

8.4.3 Comparing acceleration and deceleration

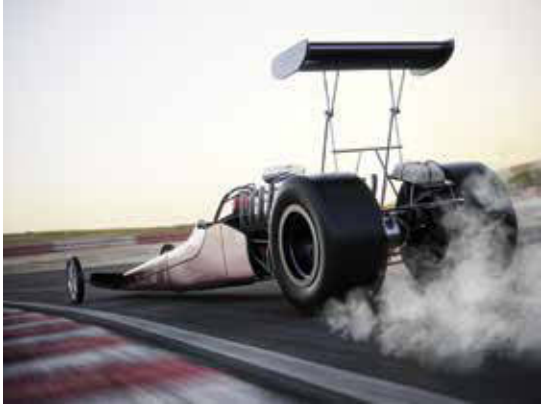

FIGURE 8.17 The sport of drag racing is a test of acceleration.

The sport of drag racing is a test of acceleration. From a standing start, cars need to cover a distance of 400 metres in the fastest possible time. To do this, they need to reach high speeds very quickly. The fastest drag-racing cars can reach speeds of more than 500 km/h in less than 5.0 seconds.

The average acceleration of a drag-racing car that reaches a velocity of 506 km/h in 4.6 seconds is:

$$\begin{aligned}\text{average acceleration} &= \frac{\text{change in velocity}}{\text{time taken}}\\ &= \frac{\text{final velocity} - \text{initial velocity}}{\text{time taken}}\\ &= \frac{506\ \text{km/h} - 0\ \text{km/h}}{4.6\ \text{s}}\\ &= \frac{140\ \text{m/s}}{4.6\ \text{s}}\ \text{(convert 506 km/h to m/s by dividing 506 km/h by 3.6)}\\ &= 31\ \text{m/s}^2\end{aligned}$$

It means that, on average, the car increases its speed by 31 m/s each second (31 m/s^2). If this is examined in km/h, the car's speed increases 110 km/h every second!

Once the drag-racing car has completed the required distance of 400 metres, it needs to stop before it reaches the end of the track. The fastest cars release parachutes so that they can stop in time. The acceleration of a car that comes to rest in 5.4 seconds from a speed of 506 km/h is:

$$\begin{aligned}\text{average acceleration} &= \frac{\text{change in velocity}}{\text{time taken}}\\ &= \frac{\text{final velocity} - \text{initial velocity}}{\text{time taken}}\\ &= \frac{0\ \text{km/h} - 506\ \text{km/h}}{5.4\ \text{s}}\ \text{(convert 506 km/h to m/s by dividing 506 km/h by 3.6)}\\ &= \frac{-140.5\ \text{m/s}}{5.4\ \text{s}}\\ &= -26\ \text{m/s}^2\end{aligned}$$

This means, on average, that the car decreases its speed by 26 m/s each second (or by 94 km/h each second).

DISCUSSION

A student wrote a statement that 'A positive value acceleration always means an object must be speeding up'. Do you agree with this statement? Discuss reasons you might agree or disagree with this.

elog-0709

INVESTIGATION 8.2

Drag strips

Aim

To analyse the motion of an accelerating object using ticker tape

Materials

- ticker timer
- power supply
- toy car (or dynamics trolley)
- clear length of bench at least 60 cm long
- G-clamp
- ticker tape (in 60 cm lengths)
- sticky tape or masking tape

Method

1. Clamp the ticker timer firmly to the edge of a table or bench so that you will be able to pull 60 cm of ticker tape through it. Connect the ticker timer to the AC terminals of the power supply and set the voltage as instructed by your teacher.
2. Thread one end of the ticker tape through the ticker timer so that it goes under the carbon paper disc.
3. Attach the end of the ticker tape to the toy car or trolley.
4. Turn on the power supply and check that the ticker timer leaves a black mark on the ticker tape.
5. Model a drag-racing car by pushing the toy car or trolley forward, starting from rest, so that it reaches a maximum speed near the halfway mark. Make it come to a gradual stop near the end of the 'track'.
6. Remove the ticker tape and mark off the first clear dot and every fifth dot after the first. Each interval between the marks represents a time of $\frac{5}{50}$ of a second; that is, 0.1 seconds. Measure the distance travelled during each 0.1 second interval and write it on your tape. Label the intervals as interval 1, interval 2, interval 3 and so on.

Results

1. Construct a table like the following in which to record your data. Calculate the average speed during each interval and record it in the table.

TABLE Distances and speeds determined from ticker tape

Interval	Distance travelled (cm)	Average speed (cm/s)
Example	3.6	$\frac{3.6\text{ cm}}{0.1\text{ s}} = 36$
1		
2		
3		

2. Now cut your ticker tape into 0.1 second intervals and use the strips as described in Investigation 8.1 to construct a graph of speed versus time.

Discussion

1. Describe the motion of the toy car or trolley during the period over which it was recorded. Ensure that the words *speed, accelerated* and *decelerated* are used in your description.
2. Between which intervals was the acceleration:
   a. positive?
   b. negative?
3. During which interval did the greatest average speed occur?
4. When did the greatest positive acceleration take place?
5. Identify the dependent, independent and controlled variables in your investigation.
6. Comment on the accuracy and precision of your results.

Conclusion

Write a conclusion for this investigation, summarising the motion of the toy car.

on Resources

eWorkbook Acceleration (ewbk-6478)

Video eLesson Drag racing (eles-2735)

assess on Additional automatically marked question sets

8.4 Exercise

learnON

To answer questions online and to receive **immediate feedback** and **sample responses** for every question, go to your learnON title at www.jacplus.com.au.

Select your pathway

LEVEL 1	LEVEL 2	LEVEL 3
Questions	Questions	Questions
1, 2	3, 5, 7	4, 6

Remember and understand

1. Consider the accelerator in a car. With reference to its use, why is it referred to as an accelerator?
2. Explain the difference between acceleration and deceleration with the help of a numerical example or a well-labelled diagram.

Apply and analyse

3. A car that has stopped at a set of traffic lights sets off when the lights turn green. It increases its speed by 5 m/s during each of the first 3 seconds after it sets off, and by 3 m/s during the following 2 seconds.
   a. Calculate the speed at the end of the following time periods.
      i. 1 s
      ii. 2 s
      iii. 5 s
   b. Determine the average acceleration of the car during the first 5 seconds after it sets off.
4. Two drag cars are racing next to each other. The first car increases its speed to 122 m/s in 7.5 seconds. The second car increases its speed to 137 m/s in 9.2 seconds.
   a. Calculate the acceleration of each car.
   b. Which car has the greater acceleration.
   c. If both cars reach a top speed of 512 km/h and it takes them 8.3 seconds to decelerate to 0 km/h, what is the magnitude of this deceleration in m/s^2?

Evaluate and create

5. SIS The following table shows data collected by students in a ticker-tape experiment where a trolley rolls down a gently sloping ramp. The total distance travelled after each dot is recorded.

TABLE Distance and velocity over different times for trolley on a sloping ramp

Time (ms)	Distance (mm)	Velocity (mm/ms)
20	1	0.05
40	4	0.15
60	9	0.25
80	16	0.35
100	25	0.45
120	36	0.55
140	50	0.65
160	67	0.75

   a. Plot a graph of average velocity against time.
   b. Comment on the shape of your graph; what does it show?
   c. Calculate the average acceleration of the trolley.
   d. Suggest how the students could improve the precision of their experiment.

6. SIS Repeat investigation 8.2 using data-logging equipment and a motion detector (or research expected results). Print a hard copy of your graph.
   a. On a copy of your graph, use coloured pencils or a highlighter pen to indicate the part of the graph that shows the car or trolley speeding up. Use a different colour to indicate the part of the graph that shows the car or trolley slowing down.
   b. What is the maximum speed of the car or trolley?
   c. At what time was the maximum speed reached?
   d. How would your graph be different if the trolley sped up more quickly, yet still reached the same maximum speed?
   e. Calculate the average acceleration of the car or trolley used in your own experiment.
7. SIS A student running a race wishes to find their acceleration in the first 5 seconds after the starter gun goes off.
   a. Design an investigation that would allow for this to be tested, including any equipment that may be used.
   b. Comment on the accuracy and precision of the data you would collect through your method.

Fully worked solutions and sample responses are available in your digital formats.

8.5 Forces and Newton's First Law of Motion

LEARNING INTENTION

At the end of this subtopic you will be able to explain what forces are and how an object will stay in its state of motion or rest unless an external unbalanced force is applied.

8.5.1 What is a force?

A **force** is a push, pull or twist applied to one object by another. It is a vector quantity, which means it requires a magnitude and a direction to describe it. The unit of force is the **newton** (N), named after the famous scientist Sir Issac Newton, who discovered the three laws of motion.

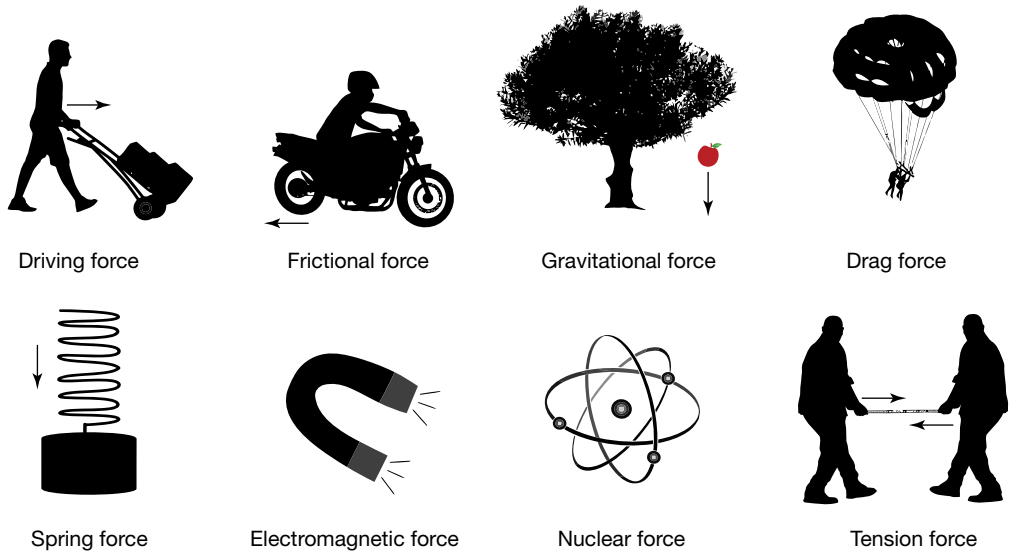

FIGURE 8.18 Some different types of forces

The four fundamental forces in nature are:

- *Gravitational force:* This is the force of attraction between two objects with **mass**, often referred to as gravity. It is the weakest of the four fundamental forces.
- *Electromagnetic force:* This is the force associated with electric and magnetic fields. It describes interactions between charged particles. They can be split into two types of forces: magnetic forces and electrostatic forces.
- *Strong nuclear forces:* These forces are only observed inside the nucleus of an atom. They are the strongest of all the forces, and are beyond the scope of this topic.
- *Weak nuclear forces:* These forces are associated with particle transformations within the nucleus, and are beyond the scope of this topic.

Other types of forces can be described in various ways, including:

- *Normal force:* The reaction force applied by a surface at right angles to the surface in response to a push on it by an object. That push could be supplied by the gravitational force on the object or other forces; for example, a push on the surface by your hand or a bouncing ball.
- *Resistive forces:* The forces applied to an object to prevent or oppose its motion. Examples of resistive forces are drag and friction.
- *Thrust or driving forces:* The forces causing an object to move or accelerate forward. These might be supplied by the ground when you push back on it, by the water when you move an oar backwards through it or by a rocket blast during its launch.
- *Tension or compression forces:* The forces caused by pulling on an object to stretch it or pushing on an object to compress it.

force a push, pull or twist applied to one object by another, measured in newtons (N)

newton unit of force defined as the force required to provide a mass of 1 kg with an acceleration of 1 m/s^2

mass the amount of matter in an object

Calculating the force due to gravity at the earth's surface

The force of gravitational attraction on an object towards a huge body such as a planet is called **weight**. Weight is a force and is, therefore, measured in newtons (N). (Often, the terminology of weight and force due to gravity are used interchangeably.)

Close to the Earth's surface, this force is calculated as F g = mg, where $\boldsymbol{g}$ is the Earth's gravitational field strength (acceleration due to the Earth's gravitational field), which is equal to approximately 9.8 m/s^2. This is a special case of Newton's second law applied to an object in free fall; that is, when the only force acting on an object is the force due to gravity.

Force due to gravity

The weight or the force due to gravity (in newtons) of any object can be calculated using the formula:

$$\boldsymbol{F}_g = m\boldsymbol{g}$$

Where $\boldsymbol{m}$ is the mass (in kg)

$\boldsymbol{g}$ is the Earth's gravitational field strength (in N / kg)

$\boldsymbol{F}_g$ is the force due to gravity (in N).

At the Earth's surface, the gravitational field strength is 9.8 N/kg. That is, the gravitational force acting on each kilogram of mass is 9.8 N.

Mass or weight

Weight is different from mass. Mass is the amount of matter in an object and is measured in kilograms (kg). It is a scalar quantity not vector such as weight. The mass of an object stays same everywhere (that is, it is the same on Earth or the Moon); however, its weight changes according to the gravitational field strength where the object is located. For example, consider an object with a mass of 50 kg on Earth. As the mass of the object remains unchanged, the object will have same the mass on the Moon or Mars. The weight of the object can be calculated using the force due to gravity formula.

weight the force due to gravity on an object

Force due to gravity on Earth:

$$m = 50 \text{ kg}, \boldsymbol{g}_{\text{Earth}} = 9.8 \text{ N/kg}$$
$$\boldsymbol{F}_g = m \times \boldsymbol{g}_{\text{Earth}}$$
$$= 50 \times 9.8$$
$$\boldsymbol{F}_g = 490 \text{ N}$$

Force due to gravity on the Moon:

$$m = 50 \text{ kg}, \boldsymbol{g}_{\text{Moon}} = 1.6 \text{ N/kg}$$
$$\boldsymbol{F}_g = m \times \boldsymbol{g}_{\text{Moon}}$$
$$= 50 \times 1.6$$
$$\boldsymbol{F}_g = 80 \text{ N}$$

The 50 kg object will weigh 490 N near the Earth's surface but only 80 N on the surface of the Moon.

DISCUSSION

Near the Earth's surface the value of ***g*** is 9.8 kg/N (or m/s^2). On the Moon, however, this value is around 1.6 kg/N. Discuss why those on the Moon describe a feeling of 'weightlessness'.

on Resources

eWorkbook Force and gravity (ewbk-6480)

8.5.2 Adding forces

Forces are vector quantities. That means that direction is important. When two forces are applied in the same direction, you can simply add the magnitudes. If forces are acting in opposite directions, they oppose each other and their magnitudes must be subtracted.

If the **net force** (the result of combining all of the forces) is zero, the forces are balanced. If the force in one direction is greater than the force in the opposite direction, the forces are unbalanced.

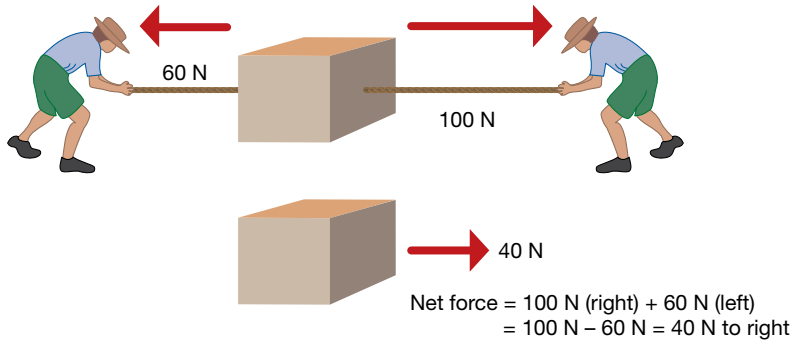

FIGURE 8.19 Net forces can be calculated when forces are unbalanced using sign and direction convention.

For example, when two men pull in opposite directions on the box shown in figure 8.19, the net force is 40 N to the right.

In figure 8.19, the force due to gravity and the normal forces have not been considered. Because the surface is horizontal, the force of gravity (weight) acting on the box and the upward normal force are equal in size and opposite in direction. In other words, they are balanced. The vertical forces add up to zero.

net force the net (total or resultant) force of two or more forces acting on an object

int-5894

8.5.3 Newton's laws

Sir Isaac Newton's laws of motion were first published in 1687, many years before buses, cars, trains and aeroplanes were invented. He realised that it wasn't enough to say that an object moved because of forces acting on it. A book sitting on a perfectly level table has forces acting on it, namely weight and a normal reaction force. It doesn't move because those forces are balanced and no horizontal forces are moving the book across the table.

Newton's three laws of motion explain the effect of all of the forces acting on the motion of objects.

Newton's laws of motion

1. **Newton's First Law of Motion** states that an object will remain at rest, or will not change its speed or direction, unless it is acted upon by an outside, unbalanced force.
2. **Newton's Second Law of Motion** states that the acceleration of an object depends on the size of the net (total or resultant) force and the mass of the object.
3. **Newton's Third Law of Motion** states that for every *action* there is an equal and opposite *reaction*. That is, when an object applies a force to a second object, the second object applies an equal and opposite force to the first object.

8.5.4 Newton's first law

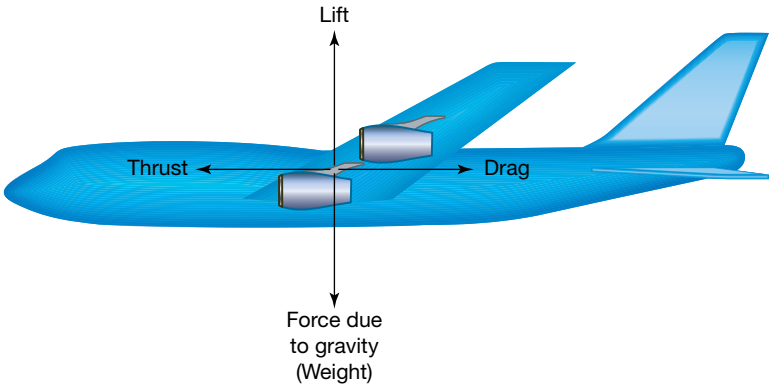

FIGURE 8.20 The plane flies at a steady speed because no unbalanced net force is acting on it.

It isn't just stationary objects that have balanced forces on them. Imagine an aeroplane flying through the air at a constant height (see figure 8.20). The magnitude of the **thrust** on the plane is equal to the magnitude of the drag produced as the plane pushes through the air. The magnitude of the lift is also equal to the magnitude of the force due to gravity. Forces are vectors, so because these forces are the same size but in opposite directions, the net force on the plane is equal to zero. This means that the plane travels at a steady speed because it cannot accelerate without an unbalanced net force.

ewbk-6482

int-8151

In many manoeuvres that you may experience as a passenger on a bus, an unbalanced force must act on the vehicle to make it change its speed or direction.

For example, the bus stops suddenly when the brakes are applied. The resistance forces are large and there is no thrust. Your seat is rigidly attached to the bus, so it also stops suddenly. However, the resistance forces are not acting on you. You continue to move forward at the speed that you were travelling at before the brakes were applied until there is a force to stop you. That force could be provided by a seatbelt, the back of any seat in front of you, a passenger in front of you or you desperately holding onto a handrail!

When the bus makes a sudden right turn, the unbalanced net force acting on the bus to change its direction is not acting directly on you. You continue to move in the original direction. The inside wall of the bus moves to the right but you don't. So it seems like you've been flung to the left.

thrust forward push

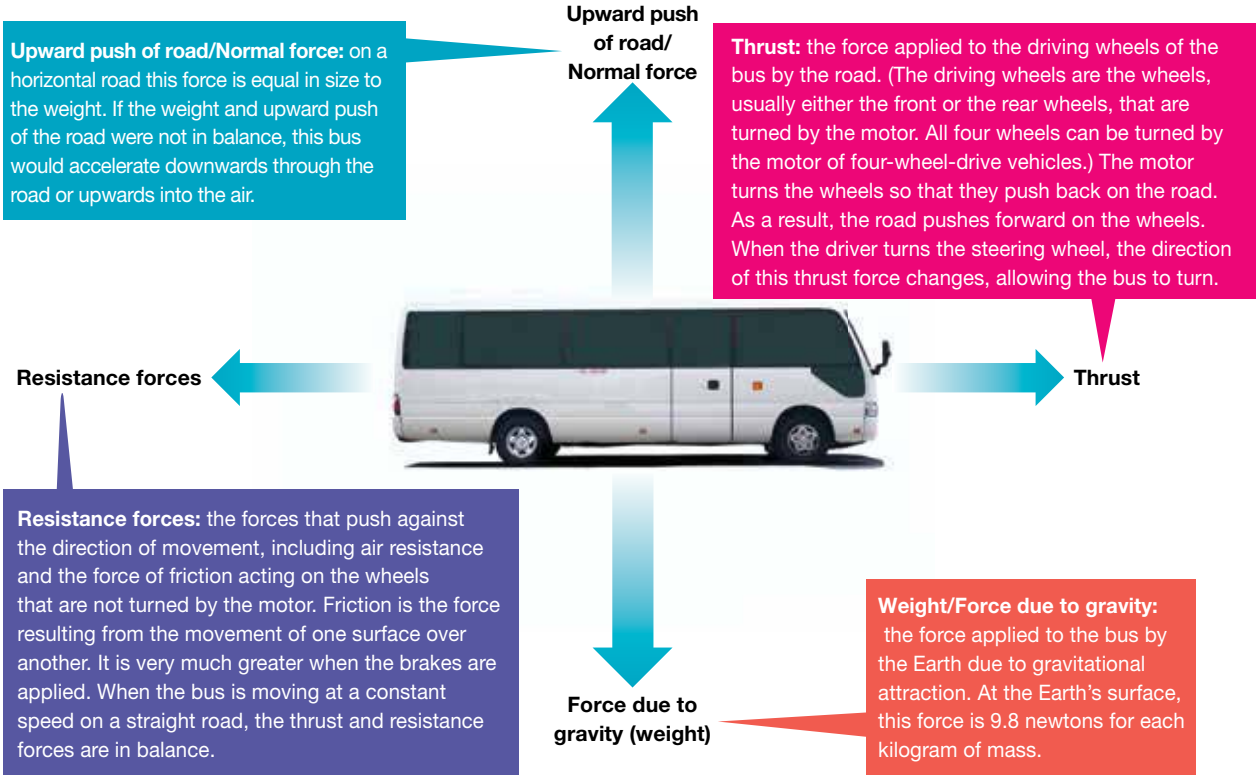

FIGURE 8.21 The forces acting on a moving bus. The forces are in balance when the bus is not changing speed or direction.

Figure 8.21 shows the forces acting on a bus moving along a straight, horizontal road at a constant speed. The upward push of the road must be the same as the weight. If that were not the case, the bus would fall through the road or be pushed up into the air. If the thrust is greater than the resistance forces, the bus accelerates. If the resistance forces are greater than the thrust, the bus slows down, or decelerates.

Only two significant forces are acting on you as a passenger of the bus when its speed is steady:

- your weight; that is, the force applied on you by the Earth's gravitational attraction
- the push of the bus seat, which pushes upwards and forwards. The upward part of this force is just enough to balance your weight. The forwards part of this force is what keeps you moving at the same speed as the bus.

FIGURE 8.22 The magician pulls the tablecloth without moving the expensive crockery.

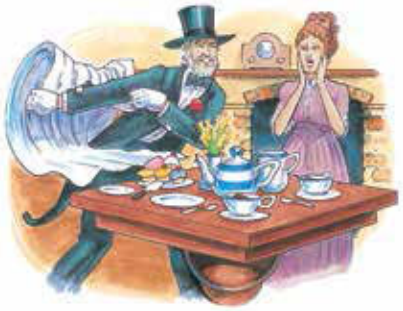

8.5.5 Newton's first law and inertia

How does the magician pull the tablecloth without moving everything else in figure 8.22? The expensive crockery on the table is quite safe if the magician is fast enough. **Newton's First Law of Motion**, also known as the law of inertia, provides an explanation. The magician is pulling on the tablecloth — not on the expensive crockery. A small unbalanced force is acting on the crockery due to friction. However, if the tablecloth is pulled away quickly enough, this force does not act for long enough to make the crockery move. If the tablecloth is pulled too slowly, the force of friction on the crockery will pull it off the table as well.

Newton's First Law of Motion law that states that an object remains at rest or continues to move with the same speed in the same direction unless acted on by an outside, unbalanced force

Inertia is the property of objects that makes them resist changes in their motion. The inertia of the crockery keeps it on the table. The inertia of the tablecloth is not large enough to allow it to resist the change in motion. The greater the mass of an object, the more inertia it has. For example, it takes a much larger force to change the motion of a cricket ball than it does for a table tennis ball travelling at the same speed.

inertia property of objects that makes them resist changes in their motion

ACTIVITY: Observing inertia

Try pulling an A4 sheet of paper out from under a 20-cent coin. Then try it with a 5-cent coin. Do this a few times for each coin and explain your observation using Newton's first law.

elog-0711

INVESTIGATION 8.3

Forces on cars

Aim

To investigate the forces acting on a toy car

Materials

- toy car

Method

1. Rest a toy car on a smooth, level surface.
2. Push the car quickly forwards and then let it go.

Results

Note down your observations.

Discussion

1. Would you expect individuals to get the same results with the same method? Suggest ways to improve the method that may allow for this.
2. What forces are acting on the car while it is at rest?
3. How do you know that more than one force is acting on the car while it is at rest?
4. Are the forces on the car in balance after you stop pushing? How do you know?
5. Which force or forces cause the car to slow down after you stop pushing it forwards?
6. How would the car's motion be different if you pushed it forwards and let it go on the following?
   a. A much smoother surface
   b. A rough surface

Conclusion

Summarise your findings from this investigation, linking back to your aim.

on Resources

eWorkbook	Inertia and motion (ewbk-6484)
Video eLessons	Science demonstrations (eles-1076) Newton's laws (eles-0036) Inertia (eles-2736)
Interactivity	Newton's laws (int-0055)
Weblink	Forces and motion
assesson	Additional automatically marked question sets

8.5 Exercise

learnON

To answer questions online and to receive **immediate feedback** and **sample responses** for every question, go to your learnON title at www.jacplus.com.au.

Select your pathway

LEVEL 1	LEVEL 2	LEVEL 3
Questions	Questions	Questions
1, 2, 8	4, 6, 7, 10	3, 5, 9, 11

Remember and understand

1. Describe the force that prevents a bus from falling through the surface of a road.
2. Describe two forces that resist the forward motion of a bus.
3. Explain how inertia is related to Newton's First Law of Motion.
4. Explain the difference between mass and weight.

Apply and analyse

5. The gravitational field strength on Mars is only 3.7 N/kg. Calculate your weight on Mars.
6. MC A small boat is resting on a beach. The owner tries to drag it down to the sea. She pulls with a force of 2000 N but the boat does not move. What was the value of friction?
   - A. Greater than 2000 N
   - B. Equal to 2000 N
   - C. Less than 2000 N
   - D. There is no friction
7. Use your memories of bus trips to help you answer the following questions. Assume that you are comfortably seated, not wearing a seatbelt and that the bus seats have no head restraints.
   - a. Describe your immediate resulting motion (as a passenger on the bus) if the bus performed the following manoeuvres.
     - i. A very quick start from rest
     - ii. A forward motion at constant speed
     - iii. A very sharp right turn
     - iv. A slow left turn
     - v. An emergency stop from a speed of 60 km/h
     - vi. A forward jerk as the bus is struck from behind by another vehicle
   - b. During which of the manoeuvres listed in part (a) does the bus move with the same speed and direction as the passenger?
   - c. Explain how properly fitted seatbelts would change the resulting motion of the passenger.
   - d. Explain how a head restraint would change the resulting motion of the passenger in a bus that is struck from behind.
8. In each scenario, identify if the thrust or the resistance force acting on the bus is larger. Explain each of your responses.
   - a. Increasing speed
   - b. Decreasing speed
   - c. Constant speed

Evaluate and create

9. Explain in terms of Newton's First Law of Motion why you should never step off a bus, tram or train before it has completely stopped. Present this as a poster, report, brochure or campaign.

10.

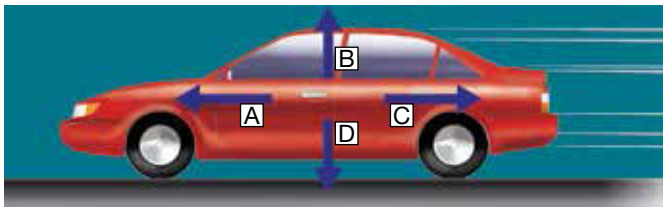

The car shown in the figure is travelling to the left at a constant speed. The four major forces acting on the car are represented by arrows labelled A, B, C and D.
   a. State which two forces combine to provide the force represented by arrow C.
   b. Describe how the size of the force represented by arrow A compares with that of arrow C.
   c. Describe two different changes in the forces acting on the car that could cause it to slow down.
   d. Use a toy car to model different magnitudes of C by pushing the car along surfaces with different amounts of friction. Summarise your investigation and findings.

11. SIS Read the following newspaper article and answer the questions.
   a. Explain why the passengers and crew were injured during the flight.
   b. What was really being thrown around — the passengers or the aircraft? Explain your answer.
   c. How would a seatbelt protect a passenger in an incident like the one described?

SEVERAL HURT WHEN UNITED FLIGHT HITS TURBULENCE

WELLINGTON, New Zealand (AP) — A United Airlines flight from Sydney to San Francisco detoured to Auckland late Wednesday local time after several people on board were injured when the plane hit severe turbulence over the Pacific Ocean, an airline spokesman said.

A female cabin attendant broke a leg and a male cabin crew member had back and shoulder injuries from being thrown around in the turbulence.

Three passengers were taken to hospital with 'bruising and muscular discomfort'. Two other passengers with minor injuries were treated by ambulance staff at the airport.

Passenger Julie Greenwood told *The New Zealand Herald* newspaper the turbulence lasted about 30 seconds. 'It was like an earthquake in the air — I was lifted out of my chair twice,' she said.

Airline spokesman Jonathan Tudor in Auckland told *The Associated Press* that United Airlines flight 862, carrying 269 passengers and 21 crew, had taken off from Sydney at 3:35 pm New Zealand time and flew into 'clear air turbulence' after about four hours.

Those who were uninjured would be housed overnight in Auckland hotels, he added. It was not immediately clear when the flight would continue on to San Francisco.

Mary Brander, 77, from Sydney, said the bottom seemed to be falling out of the plane when it struck the turbulence.

'One minute we were in clear blue sky and it hit,' she told *The New Zealand Herald*.

Used with permission of The Associated Press Copyright © 2014. All rights reserved.

Fully worked solutions and sample responses are available in your digital formats.

8.6 Newton's Second Law of Motion

LEARNING INTENTION

At the end of this subtopic you will be able to apply Newton's second law to determine the acceleration of an object.

8.6.1 Newton's Second Law of Motion

Newton's Second Law of Motion describes how the mass of an object affects the way that it moves when acted upon by one or more forces.

Newton's second law of motion

Newton's second law can be expressed as:

$$\boldsymbol{F}_{net} = m\boldsymbol{a}$$

Where $\boldsymbol{a}$ is the acceleration (in m/s^2)

$\boldsymbol{F}_{net}$ is the net force on the object (in N)

m is the mass of the object (in kg).

Newton's Second Law of Motion law that states that the acceleration of an object is equal to the total force on the object divided by its mass

This formula describes the observation that larger masses accelerate less rapidly than smaller masses acted on by the same total force. For example, a car will accelerate faster with only the driver inside than when it is fully loaded down with passengers. The forward thurst acting on the car is the same in both cases; however, the greater mass means that the same force has produced less acceleration.

The formula also describes how a particular object accelerates more rapidly when a larger net force is applied. When using Newton's Second Law of Motion it is important to remember that an object's acceleration will always be in the same direction as the net force acting on the object.

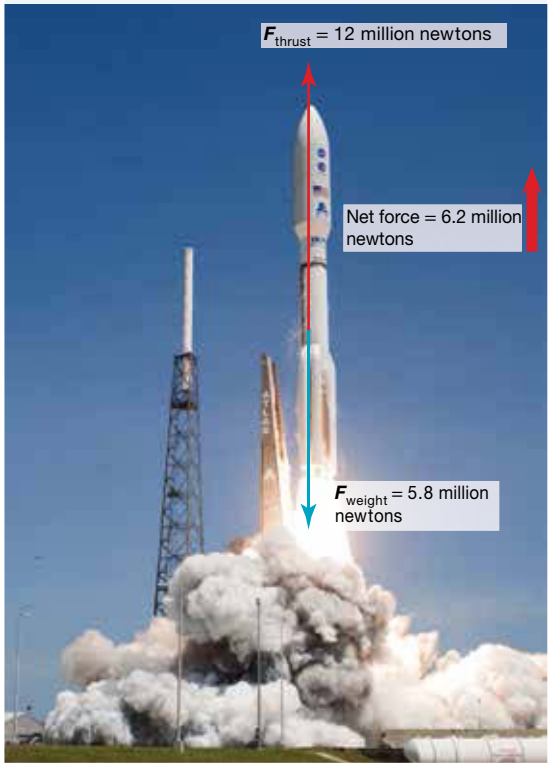

FIGURE 8.23 A spacecraft is launched by powerful rockets — yet it seems to take a long time to get off the ground. Newton's second law provides an explanation.

8.6.2 Newton's second law in action

The launching of any rocket at Cape Canaveral in Florida is a spectacular sight. At launch, a rocket like the one pictured in figure 8.23 has a mass of about 580 000 kilograms. Most of this mass is fuel, which is burned during the launch.

Two forces are acting on such a spacecraft, including the main rocket and four or five smaller boosters, as it blasts off:

- the downward pull of gravity (the 'weight'). The downward pull of gravity of the spacecraft at launch is about 5.8 million newtons.
- the upward thrust provided by the burning of fuel, which is typically about 12 million newtons.

The thrust (upwards) is about 6.2 million newtons greater than the weight (downwards). That is, the net force on the spacecraft is about 6.2 million newtons upwards.

Newton's second law can be used to estimate the acceleration of the spacecraft at blast-off:

$$\begin{aligned} \boldsymbol{a} &= \frac{\boldsymbol{F}_{\text{net}}}{m} \\ &= \frac{6\ 200\ 000}{580\ 000} \\ &= 10.7\ \text{m/s}^2\ \text{upwards} \end{aligned}$$

In other words, the spacecraft gains speed at the rate of only 10.7 m/s (or 39 km/h) each second. Its acceleration is upwards because the net force on the spacecraft acts in an upwards direction.

Newton's second law also explains why the small acceleration at blast-off is not a problem. As the fuel is rapidly burned, the mass of the space shuttle decreases. As this happens, the acceleration gradually increases, and the space shuttle gains speed more quickly.

elog-0713

INVESTIGATION 8.4

Force, mass and acceleration

Aim

To investigate Newton's Second Law of Motion

Materials

- dynamics trolley
- string
- one 2 kg mass
- masking tape
- pulley
- four 500 g masses
- stopwatch
- metre ruler

Method

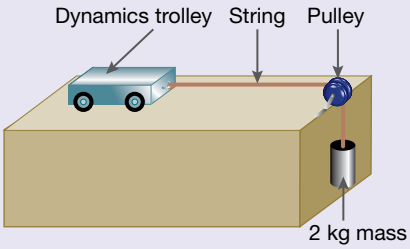

1. On your benchtop, use the masking tape and the metre ruler to mark out the starting line and finishing line for a 1-metre course for your dynamics trolley.
2. Tie one end of the string to your trolley. Place the trolley at the starting line and bring the string forward so that it passes over the finish line and then hangs over a pulley at the end of the bench. Tie the 2 kg mass to this end of the string. Hold the trolley in place while you do this (see the figure provided).
3. Start the stopwatch at the same moment the trolley is released, and time how long the unladen trolley takes to cross the finish line. Enter the time in the data table. Repeat this step twice more and then determine the average race time.
4. Place a 500 g mass on the trolley and repeat the previous step.
5. Repeat the experiment for increasing masses of 1000 g and 1500 g.

Results

Copy and complete the following table.

TABLE The effect of a changing mass on the acceleration of a moving trolley

Mass on the trolley (g)	Time (s)			
	Trial 1	Trial 2	Trial 3	Average
0				
500				
1000				
1500				

Discussion

1. Identify the dependent, independent and controlled variables in this investigation.
2. Which of the trolleys had the fastest race time? How can you tell if it had the greatest acceleration?
3. The equation $d = ut + \frac{1}{2}at^2$ allows you to calculate the size of the acceleration that was acting on the trolley each time, where d = distance, u = starting speed, and t is the average race time to cover the distance. Because d = 1 m and u = 0 m/s, this equation simplifies so that we get $a = \frac{2}{t^2}$. Use this equation and the average race times in the table to determine the average acceleration of each trolley.
4. The force due to gravity ('weight') of the 2 kg mass provided the force to move the trolley. Calculate the size of this force.
5. Was the force due to gravity of the 2 kg mass the only force acting on the trolley? What other forces can you identify that would have affected the trolley's acceleration?
6. Were the forces acting on the trolley each time balanced or unbalanced? How can you tell?
7. Give a general statement about the relationship between the mass of the trolley and its acceleration when a constant force is applied.

Conclusion

Write a conclusion summarising the findings in this investigation, linking back to the aim.

on Resources

eWorkbook Newton's second law (ewbk-6486)

Video eLesson The Space Shuttle (eles-2737)

assesson Additional automatically marked question sets

8.6 Exercise

learnon

To answer questions online and to receive **immediate feedback** and **sample responses** for every question, go to your learnON title at www.jacplus.com.au.

Select your pathway

LEVEL 1	LEVEL 2	LEVEL 3
Questions	Questions	Questions
1, 4	2, 3, 6	5, 7

Remember and understand

1. Express Newton's second law in symbols.
2. Explain why the acceleration of a spacecraft being launched increases as it rises. Use an equation to justify your answer.

Apply and analyse

3. Determine the total force that would cause a 1.5 kg glass salad bowl to accelerate across a table at 0.30 m/s^2.
4. A 10 kg sled is pulled across the snow so that the total force acting on it is 12 N. Calculate the average acceleration of the sled.
5. Two identical toy carts, A and B, each with a mass of 1.0 kg, are pushed across a smooth, level tabletop with the same force. One of them contains a heavy brick. Cart A accelerates more rapidly than cart B.
   a. Which toy cart contains the brick? Justify your answer.
   b. If the acceleration of cart A is 2.0 m/s^2, calculate the total force acting on each cart.
   c. If the acceleration of cart B is 0.5 m/s^2, calculate the mass of the brick.

Evaluate and create

6. A man pulls a cart with a force of 500 N. The friction opposing the motion is 200 N. If the cart has a mass of 60 kg, calculate the acceleration of the cart. Draw a diagram to show this scenario.
7. SIS A parachutist jumps out of a plane. Using a device to measure drag, the parachutist records the air resistance that she experiences as she falls. The data is in the following table.

TABLE The change in friction force over time acting on a parachutist

Time (s)	Friction force (N)
0	0
2	400
4	725
6	950
8	1000
10	1000
12	2500
14	1650
16	1000
18	1000
20	1000

a. Plot a graph of the friction force against time.
b. From your data, estimate the weight of the parachutist. Explain, using the idea of the net force, how you arrived at your answer.
c. Calculate the acceleration of the parachutist at 12 seconds into the fall.

Fully worked solutions and sample responses are available in your digital formats.

8.7 Newton's Third Law of Motion

LEARNING INTENTION

At the end of this subtopic you will be able to apply Newton's third law to two interacting objects.

8.7.1 It takes two

Newton's Third Law of Motion states that for every **action** there is an equal and opposite **reaction**.

That is, when an object applies a force to a second object, the second object applies an equal and opposite force to the first object of the same type.

The first two laws of motion look at the forces on an object — singular. They describe the effect of those forces on that one object. Newton's third law is different. It is the only law where you have to identify which two objects are interacting with each other. The two objects will experience the same size of force but in opposite directions.

Newton's Third Law of Motion law that states for every action, there is an equal and opposite reaction

action a force

reaction force acting in response to another force

8.7.2 Pairs of forces

Forces always occur in pairs. Sometimes this is painfully obvious. An easy way to always spot the paired force is to identify what object is pushing (providing the action force) and on what. Then you switch the objects for the reaction force.

For example, when you catch a fast-moving softball or cricket ball with your bare hands:

- The action is the force of your hands on the ball.
- The reaction is the force of the ball on the hands (which is what hurts you).

On the move with Newton's Third Law of Motion

Whether you are getting around on the ground, in the water, in the air or even in outer space, action and reaction forces are needed.

- When an athlete pushes back and down on the starting block, the starting block pushes the athlete forwards and upwards.
- The forward push of the road on the driving wheels of a car occurs only because the wheels push back on the road.
- When you swim through water, you push back on the water with your arms and legs so the water pushes you forward.

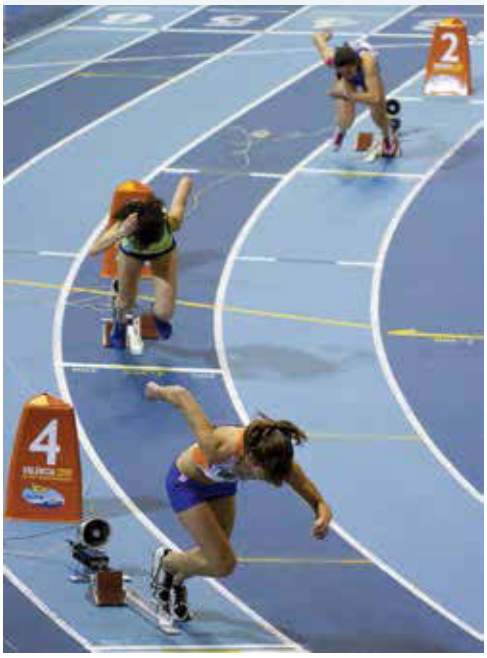

FIGURE 8.24 In order to move forward quickly, the athletes need to push back. Why?

elog-0715

INVESTIGATION 8.5

Just a lot of hot air

Aim

To observe Newton's Third Law of Motion in action

Materials

- a balloon

Method

1. Write a clear hypothesis for the investigation.
2. Inflate a balloon and hold the opening closed.
3. Release the balloon and observe its motion through the air.

Results

Describe your observations for each of the following questions.

1. What happens to the air inside the balloon when you release the balloon?
2. Which way does the balloon move as the air is pushed out?

Discussion

1. What provides the force that pushes the balloon through the air?
2. What is similar about the way in which the balloon is propelled and the way a jet engine works?
3. How is the motion of the balloon different from the motion of a jet engine?

Conclusion

Summarise your findings for this investigation, linking back to your aim and hypothesis.

8.7.3 Up and away

The force that pushes a jet aeroplane forward is provided by the exhaust gases that stream from its engines. As the jet engines push the exhaust gases backwards (an action), the gases push forwards with an equal and opposite force. This forward push is called the thrust. In order to equal or exceed the resistance to the jet's motion, the thrust needs to be very large. The huge blades inside a jet engine compress the air flowing into the engine and push it into the combustion chamber behind the blades. In the combustion chamber, fuel is added and burns rapidly in the compressed air. The exhaust gases are forced out of the engine at very high speed.

elog-0717

INVESTIGATION 8.6

Balloon rocket

Aim

To model an application of Newton's Third Law of Motion

Materials

- drinking straw (plastic)
- masking tape
- balloon (sausage-shaped if possible)
- scissors
- fishing line (about 20 m)

Method

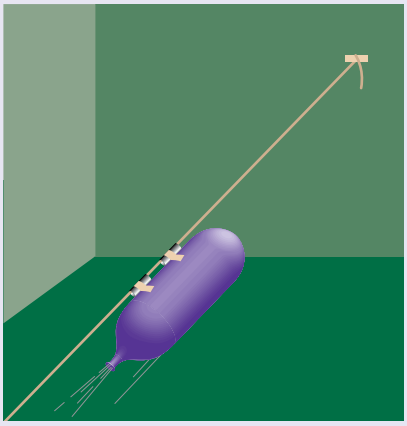

1. Write a clear hypothesis for your investigation.
2. Cut two short pieces from the drinking straw and thread a length of fishing line through them. Attach the ends of the fishing line to two fixed points so that the line is taut.
3. Inflate the balloon and hold it closed while your partner attaches it to the pieces of drinking straw with masking tape, as shown in the figure.
4. Release the balloon and observe its motion along the string.

Results

Record the total distance travelled by your balloon rocket and note down any observations made.

Discussion

1. Compare your balloon rocket with those of others in your class. What features of the balloon rocket seemed to determine its range?
2. Suggest how your balloon rocket could be improved.
3. What would be expected if your balloon was more inflated? Justify your response.

Conclusion

Summarise your findings for this investigation, linking back to your aim and hypothesis.

SCIENCE AS A HUMAN ENDEAVOUR: Blast off

The rockets used to launch spacecraft use an action and reaction pair of forces to propel themselves upwards. Like jet engines, they push exhaust gases rapidly out behind them (an action). As the rocket pushes the gases out, the gases push in the opposite direction on the rocket (a reaction).

Unlike jet engines, rockets used to launch spacecraft do not use air to burn fuel. They carry their own supply of oxygen so that the fuel can burn quickly enough to lift huge loads into space. The oxygen is usually carried as a liquid or a solid. Once a spacecraft is in orbit, smaller rockets can be used to make the craft speed up, slow down or change direction.

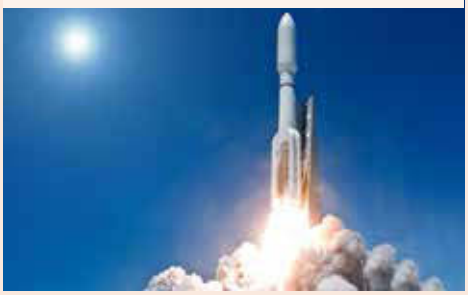

FIGURE 8.25 The rocket pushes away the exhaust gases, and the exhaust gases push the rocket forwards.

on Resources

eWorkbook	Newton's third law (ewbk-6488)
Video eLessons	Newton's third law (eles-2892) Acceleration (eles-2893)
assesson	Additional automatically marked question sets

8.7 Exercise

learnon

To answer questions online and to receive **immediate feedback** and **sample responses** for every question, go to your learnON title at www.jacplus.com.au.

Select your pathway

LEVEL 1	LEVEL 2	LEVEL 3
Questions	Questions	Questions
1, 2, 4	3, 5, 7	6, 8, 9, 10

Remember and understand

1. Describe Newton's Third Law of Motion with the help of a well-labelled diagram.
2. List three pairs of action and reaction forces. Be sure to state what each force is acting on.
3. MC When you walk forwards, which of the following provides the forward push?
   - A. The normal reaction force
   - B. Your leg muscles pushing you forwards
   - C. The reaction from the surface that you are walking on
   - D. Your weight
4. MC A yacht uses the push of the air on its sails to propel it forwards. If the push of the air on the sails is an action, what is the corresponding reaction?
   - A. The normal reaction force
   - B. The weight of the yacht
   - C. The upthrust of the water on the boat
   - D. The push of the sails on the air

Apply and analyse

5. Explain two similarities and two differences between rockets and jet engines.
6. Describe the reaction force that propels a Murray River paddleboat forwards. Use a well-labelled diagram to show clearly the action force that makes up the other part of the action–reaction pair.
7. Research and explain how a hovercraft works. State what action–reaction pairs are involved in its operation.
8. A skydiver is falling towards the Earth. Ignoring air resistance, the only force on the skydiver is their force due to gravity. State the Newton's third law paired force in this situation.

Evaluate and create

9. SIS A student has designed an investigation using a spring balance of 10 N and a spring balance of 20 N. He wishes to explore Newton's Third Law of Motion by connecting the spring balances together, with one spring balance attached to a retort stand and the other spring balance being pulled by their hand, to see if the force of the retort stand on their hand is the same as the force of their hand on the retort stand.
   a. State the dependent variable in this investigation.
   b. Suggest some improvements for this investigation.
   c. Outline a clearly reproducibile scientific method.
10. Explain the two main differences between Newton's first law and third law with the help of well-labelled diagrams.

Fully worked solutions and sample responses are available in your digital formats.

8.8 Work and energy

LEARNING INTENTION

At the end of this subtopic you will be able to explain that energy can be stored, transformed or transferred, and that transferring energy from one type to another is known as work, and calculate the work done on an object as its change in energy.

8.8.1 What is work?

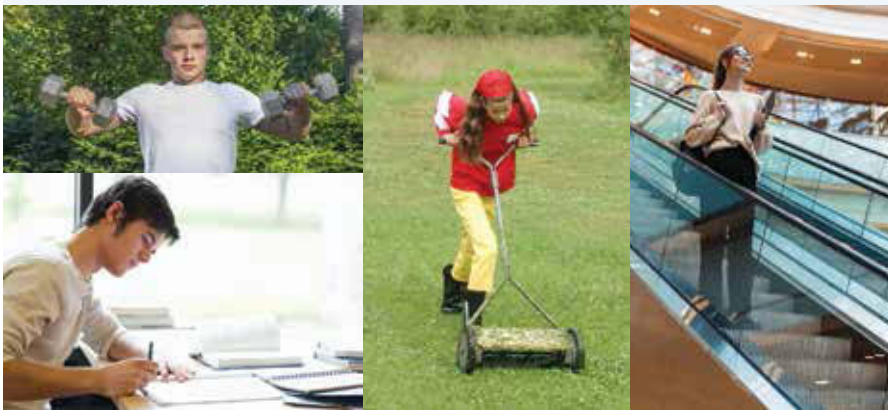

FIGURE 8.26 Different examples of work being done

When a force is applied to an object causing it to move in the direction of the force, **work** is done. A boy such as the one in figure 8.26 does work when he lifts weights — he applies an upward force and the weights move up. However, when he holds the weights still, no work is being done on the weights. He is applying an upward force equal to the downward pull of gravity on each weight, but there is no movement in the direction of that force. It is easy to get confused by this because it obviously takes effort to hold a heavy object, but the work that you do goes on in your muscles. No work is being done on the weight.

work transfer in energy that occurs when a force moves an object in the direction of the force

Out of contact

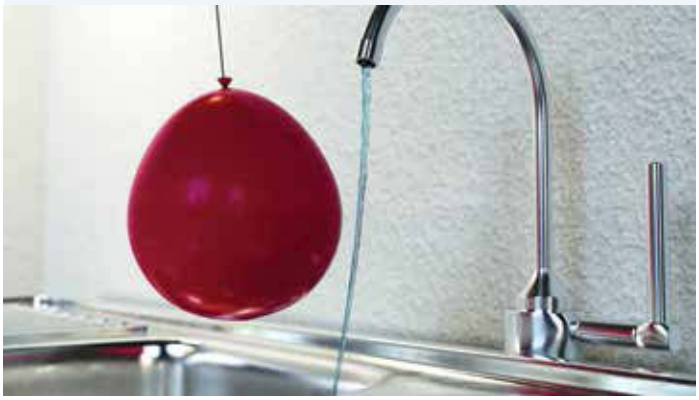

FIGURE 8.27 A non-contact force, causing work to be done on the water

In the examples in figure 8.26, the object on which the work is done is in contact with the object doing the work, and moves in the direction of the force applied to it. However, contact is not always necessary for work to be done. The Earth does work on you when you fall because of the gravitational attraction between it and you. When you pick up a small piece of paper with a charged plastic pen, work is done on the paper because of the attraction between the electric charge in the pen and the paper. When you charge a balloon and place it near a stream of water, work is done on the water, causing it to bend.

8.8.2 What is energy?

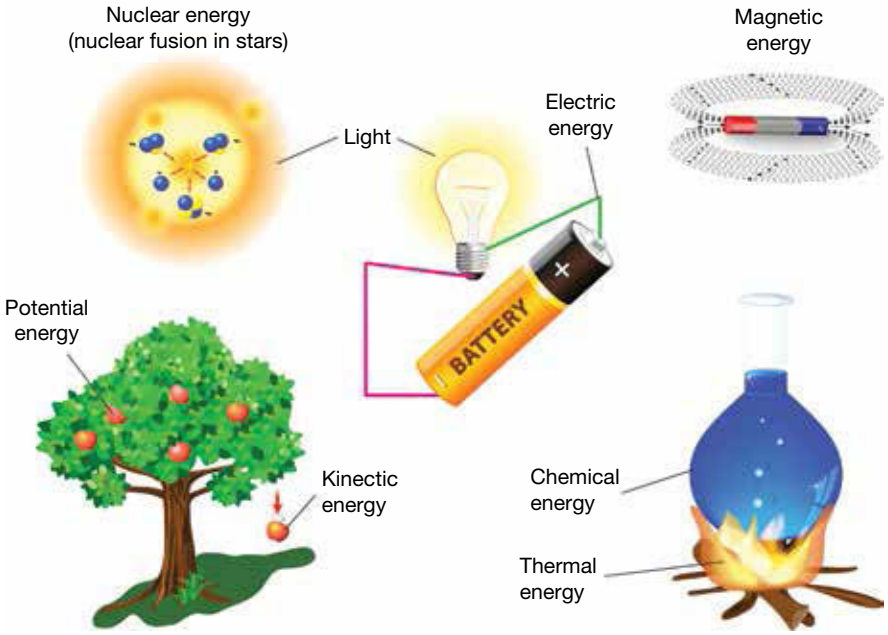

FIGURE 8.28 Forms of energy

In physics, **energy** is described as the capacity to do work. That means that energy has the ability to make things move. Some forms of energy are obvious because you can see movement. Other forms, such as the energy stored in the muscles of your body or a car battery, are not as obvious, but they have the capacity to make things move. The unit of energy is joule (J), named after the scientist James Prescott Joule.

8.8.3 The relationship between work and energy

Energy can be transferred to an object by doing work on it. Doing work on an object can also convert the energy an object possesses from one form to another.

In fact, work is a measure of change in energy. The amount of energy transferred or converted when 1 newton of force moves an object 1 metre is 1 joule.

energy the capacity of an object or a substance to do work

Work

$$W = \Delta E$$

Where W is the work done (in J)

ΔE is the change in the energy (in J).

8.8.4 Potential energy

All stored energy is called **potential energy**. Energy can be stored in several different ways.

- **Elastic potential energy** (also called strain energy) is present in objects when they are stretched or compressed. Stretched rubber bands and springs have elastic potential energy, as do compressed springs. When the spring is released, the elastic potential energy in the compressed spring is converted into kinetic energy.
- **Gravitational potential energy** is present in objects in a position from which they could fall as a result of the force of gravity. The water in a hydro-electric dam has gravitational potential energy. When the water is released, the force of gravity pulls down on it, doing work and converting the gravitational potential energy into kinetic energy.
- **Electrical potential energy** is present in objects or groups of objects in which positively and negatively charged particles are separated. It is also present when like electric charges are brought close together. The most obvious evidence of electrical potential energy is in clouds during thunderstorms. When enough electrical potential energy builds up, electrons move as lightning between clouds or to the ground.
- **Chemical potential energy** is present in all substances as a result of the electrical forces that hold atoms together. When chemical reactions take place, the stored energy can be converted to other forms of energy or it can be transferred to other atoms. Chemical potential energy is a form of electrical potential energy.
- **Nuclear energy** is the potential energy stored within the nucleus of all atoms. In radioactive substances, nuclear energy is naturally converted to other forms of energy. In nuclear reactions, such as those in nuclear power stations, in nuclear weapons and in the Sun and other stars, nuclei are split or combined. As a result, some of the energy stored in the reacting nuclei is converted into other forms of energy.

potential energy energy that is stored due to the position or state of an object

elastic potential energy the potential energy stored in a stretched or compressed object or substance

gravitational potential energy energy stored due to the height of an object above a base level

electrical potential energy energy present in objects or groups of objects in which positively and negatively charged particles are separated

chemical potential energy energy present in all substances as a result of the electrical forces that hold atoms together

nuclear energy the energy stored at the centre of atoms, the tiny particles that make up all substances

Gravitational potential energy

Gravitational potential energy is the amount of energy available to an object by virtue of its position and can be calculated as:

$$E_g = m\boldsymbol{g}\Delta h$$

Where E_g is the gravitational potential energy (in J)

m is the mass (in kg)

$\boldsymbol{g}$ is the gravitational field strength (in N/kg)

Δh is the change in height or position (in m).

Example 8: Calculating gravitational potential energy of an object

A 1.5 kg book falls from the top of a 2.3 m bookshelf. Its gravitational potential energy before falling to the ground can be calculated as follows.

$$E_g = m\boldsymbol{g}\Delta h,$$
$$m = 1.5 \text{ kg}, \Delta h = 2.3 \text{ m}, \boldsymbol{g} = 9.8 \text{ m/s}^2.$$
$$= 1.5 \times 9.8 \times 2.3$$
$$E_g = 33.8 \text{ J}$$

8.8.5 Kinetic energy

Kinetic energy is the energy possessed by an object due to its motion. Potential energy can be converted into kinetic energy. For example, when a ball is dropped from a height (and possesses gravitational potential energy) the ball is in motion and has kinetic energy.

Kinetic energy

Kinetic energy is energy due to motion of an object and can calculated as

$$E_k = \frac{1}{2}m\boldsymbol{v}^2$$

Where E_k is the kinetic energy (in J)

m is the mass (in kg)

$\boldsymbol{v}$ is the velocity of an object (in m/s).

Example 9: Calculating the kinetic energy of an object

An athlete has a mass of 60 kg and is running at a speed of 15 m/s. Her kinetic energy can be calculated as follows.

$$E_k = \frac{1}{2}m\boldsymbol{v}^2$$
$$m = 60 \text{ kg}, \boldsymbol{v} = 15 \text{ m/s}$$
$$= \frac{1}{2} \times 60 \times (15)^2$$
$$= 6750 \text{ J}$$

kinetic energy energy due to the motion of an object

EXTENSION: Work, force and distance

work done = force × distance travelled in the direction of the force

$$W = \boldsymbol{F}d$$

If the force is measured in newtons (N) and the distance is measured in metres, work done is measured in units of newton metres (N m). This unit is more commonly referred to as joules (J).

If you lift a 5-kilogram bowling ball with a force of 49 newtons (just enough to overcome its weight) to a height of 40 centimetres, the amount of work done is given by:

$$\text{work done} = \text{force} \times \text{distance}$$
$$= 49 \text{ N} \times 0.40 \text{ m}$$
$$= 19.6 \text{ Nm}$$
$$= 19.6 \text{ J}$$

By doing work on the bowling ball, you have transferred 19.6 joules of energy to it. The additional energy is stored in the ball as gravitational potential energy. This stored energy has the potential to be converted into other forms of energy or transferred to other objects. For example, if you drop the ball, the force of gravity can do work on the ball, increasing its kinetic energy at the expense of its gravitational potential energy. Kinetic energy is the energy associated with movement. If your toe happens to be in the way when the bowling ball reaches floor level, the kinetic energy is transferred to your toe — ouch!

on Resources

Video eLessons Elastic potential energy (eles-2739)
Applying force to an object (eles-2738)

assesson Additional automatically marked question sets

8.8 Exercise

learnon

To answer questions online and to receive **immediate feedback** and **sample responses** for every question, go to your learnON title at www.jacplus.com.au.

Select your pathway

LEVEL 1	LEVEL 2	LEVEL 3
Questions	Questions	Questions
2, 3, 5, 11	1, 4, 6, 7, 9	8, 10, 12

Remember and understand

1. Explain the similarities between work and energy.
2. Suggest a type of force, other than electrical and gravitational forces, that can do work on an object without being in contact with it.
3. Describe three types of energy.
4. Do you agree or disagree with the statement ‘Energy is a vector quantity’? Justify your answer.

Apply and analyse

5. Name an example of a child’s toy that converts the following.
   a. Gravitational potential energy into kinetic energy
   b. Elastic potential energy into kinetic energy
6. Classify each of the following situations as work done or no work done.
   a. An ice skater glides across the ice at constant speed
   b. A roller skater gradually comes to a stop
   c. An ice dancer is lifted into the air
   d. An ice dancer is held in the air and is moving at a steady speed
   e. An ice dancer is held in the air and is speeding up
7. Calculate how much work is done on a car when three people unsuccessfully try to push it out of the mud. Each of the three people applies a forward force of 400 N to the car (but the car does not move).
8.

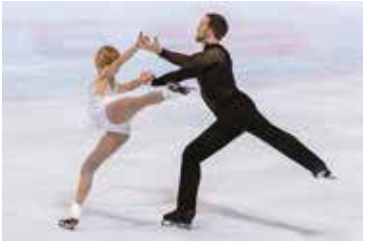

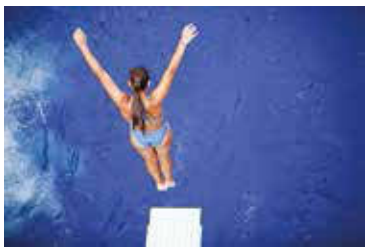

An Olympic diver with a weight of 540 N dives into a pool from a height of 10 m.
   a. Calculate the diver’s gravitational potential energy when she stands on the platform.
   b. How much of her gravitational potential energy would you expect to be converted into kinetic energy during her dive?

9. A car with a mass of 1800 kg, travelling at a constant speed, has 250 kJ of energy (250 kJ = 250 000 J). What is the speed of the car?
10. A ball with a mass of 400 g is dropped from rest from a height of 8 m. What is its speed as it reaches the ground? (***g*** = 9.8 N/kg)

Evaluate and create

11. Research and report on the life of James Joule. What did Joule achieve to deserve the honour of having the unit of energy named after him?
12. SIS Investigate and write a report on the energy changes that take place when you cut the lawn with a lawnmower. Identify the forces that do work while you are mowing the lawn and state how you would find the work done.

Fully worked solutions and sample responses are available in your digital formats.

8.9 Conservation of energy

LEARNING INTENTION

At the end of this subtopic you will be able to explain how energy can neither be created nor destroyed, but is simply stored or changed to another form. You will also be able to determine the efficiency of a system.

8.9.1 Never created, never destroyed

Whenever work is done, energy is transferred to another object or converted into another form of energy. Energy is never created or destroyed.

In fact, the total amount of energy in the universe remains constant. This observation is known as the **Law of Conservation of Energy**. The energy of a bouncing basketball is converted from kinetic energy to stored energy and back again. However, because it 'loses' energy during these conversions, it never bounces back to its original height. Nevertheless, its energy is not really lost. It is transferred to other objects — the air and the ground. The atoms in these are given more energy due to the collisions with the ball. The greater the kinetic energy of the atoms in a substance, the higher the temperature. This means that when energy is 'lost', we usually mean that it is converted to heat energy.

Law of Conservation of Energy
law that states that energy cannot be created or destroyed

SCIENCE AS A HUMAN ENDEAVOUR: How much energy is in the universe?

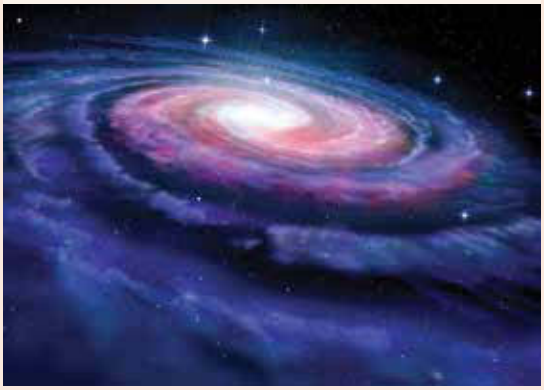

FIGURE 8.29 An illustration of the Milky Way

One of humanity's greatest ambitions must be to understand our universe, and we have developed telescopes that have studied the most distant reaches of the observable universe.

One of the most bizarre discoveries is the total amount of energy in the universe. If the theory is correct, for every particle with energy, there is an equivalent warping of space producing 'negative energy'. This means that for all of the amazing things that we can see in the universe, the total energy is … zero!

8.9.2 Ups and downs

The energy changes that take place while bouncing on a trampoline occur when work is done in turn by the force of gravity, the trampoline or the person using it.

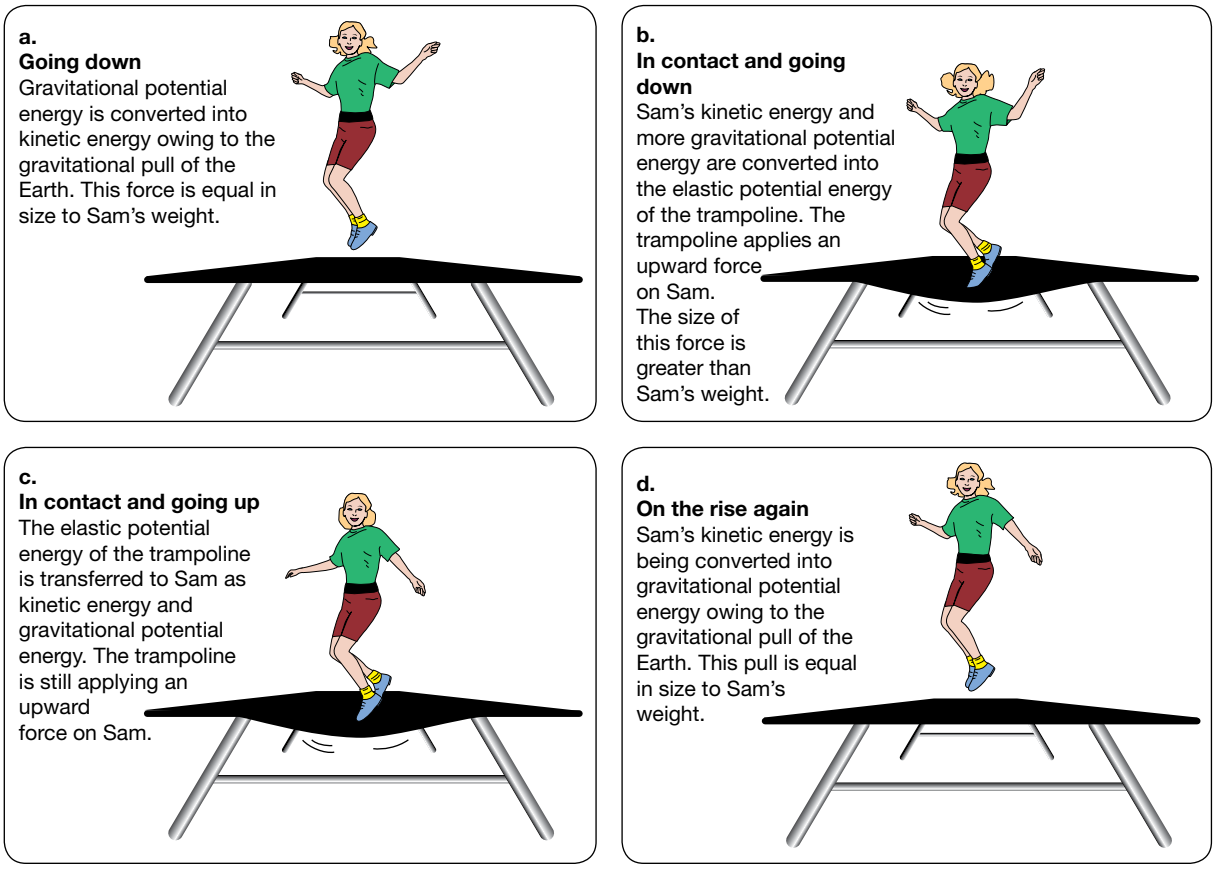

FIGURE 8.30 Changes in energy and work being done while bouncing on a trampoline

Consider the girl in figure 8.30 when she is in the air.

The energy changes involved are:

1. At the top of the bounce, work is being done by the force of gravity to increase her kinetic energy (going down) at the expense of gravitational potential energy.
2. When she lands on the trampoline, she does work on the trampoline to convert her kinetic energy into elastic potential energy in the trampoline.
3. As she is pushed back up into the air, the trampoline is doing work on her. This converts the stored elastic potential energy into her kinetic energy.
4. Some energy will be converted into heat in the material of the trampoline (and the girl).
5. As she then rises, her kinetic energy is converted back into gravitational potential energy. She will not go as high as her starting point due to the loss of energy to heat during the bounce.

In order to jump higher on the trampoline, she would have to jump at the right moment, converting the energy stored in her body to extra kinetic energy and in turn to greater gravitational potential energy.

8.9.3 Systems and efficiency

Consider a basketball bounced against a concrete surface. The basketball and the concrete surface are a system. The **efficiency** of a system is the fraction of energy supplied to a device that is useful energy. It is usually expressed as a percentage.

efficiency the fraction of energy supplied to a device as useful energy

Efficiency of a system

$$\text{efficiency} = \frac{\text{useful energy output}}{\text{energy input}} \times 100\%$$

The 'useful' energy within the system is the sum of the kinetic energy, elastic potential energy and gravitational potential energy (GPE) of the basketball. The energy input for the basketball is its initial GPE. If this system were 100 per cent efficient, the basketball would bounce back to its original height and keep bouncing forever. The useful energy output would be the same as the energy input.

Another example of this may be in a light globe. A set amount of potential energy (electrical potential energy) moves into the light globe. The aim of the light globe is to convert this into light energy. However, some heat energy is also produced. The light energy is the useful energy. The more efficient a light globe, the better it is at converting electrical energy to light energy.

Example 10: Calculating efficiency

A basketball is dropped from a height of 120 centimetres and bounces back to a height of 72 cm. The gravitational potential energy ($m\boldsymbol{g}\Delta h$) is the energy being explored that is useful.

$$\begin{aligned} Efficiency &= \frac{m\boldsymbol{g}h_2}{m\boldsymbol{g}h_1} \times 100\% \\ &= \frac{h_2}{h_1} \times 100\% \qquad (m \text{ and } \boldsymbol{g} \text{ are the same, so are cancelled out}) \\ &= \frac{72}{120} \times 100\% \\ &= 60\% \end{aligned}$$

elog-0719

INVESTIGATION 8.7

Follow the bouncing ball

Aim

To investigate the energy transfers and transformations from a bouncing ball

Materials

- tennis ball
- metre ruler

Method

1. Write a clear hypothesis for your investigation.
2. Drop the tennis ball from a height of one metre onto a hard surface. Take care that the ball is dropped from rest and not assisted on its way down.
3. Watch the top of the ball closely as it hits the ground and rebounds.
4. Measure the height of the rebound from the top of the ball to the ground.
5. Drop the ball again from the same height and measure the height to which it rebounds after a single bounce.
6. Repeat your measurements at least five times and find the average bounce height.

Results

Record your results in a table similar to the following.

TABLE The rebound height of a tennis ball

	Trial 1	Trial 2	Trial 3	Trial 4	Trial 5
Height of rebound (m)					

Discussion

1. Construct a flowchart using text descriptions similar to those used in the illustrations in this subtopic of the girl on the trampoline to show the energy changes that take place as the ball is:
   a. falling through the air
   b. slowing down while in contact with the ground
   c. speeding up just before leaving the ground
   d. rising through the air.
2. Identify the largest force that is acting on the ball as it:
   a. falls through the air
   b. is in contact with the ground
   c. rises through the air.
3. Do you agree with the statement that 'there is a loss of energy'? Justify your answer.
4. If you agree with the preceding statement, explain where this energy is lost.
5. Comment on the accuracy and precision of your results. How might you improve each of these?

Conclusion

Write a clear conclusion for your investigation, linking back to the aim and hypothesis.

8.9.4 Swinging pendulums

A pendulum is a suspended object that is free to swing to and fro. The most well-known use of pendulums is in clocks, mostly very old ones. A playground swing is simply a large pendulum and provides an excellent model of a system in which energy is alternately transformed from gravitational potential energy to kinetic energy. Without a push, the swing slows to a stop. The potential and kinetic energy of the system have dropped to zero. But that energy is not lost; it has been gradually transferred to the surroundings.

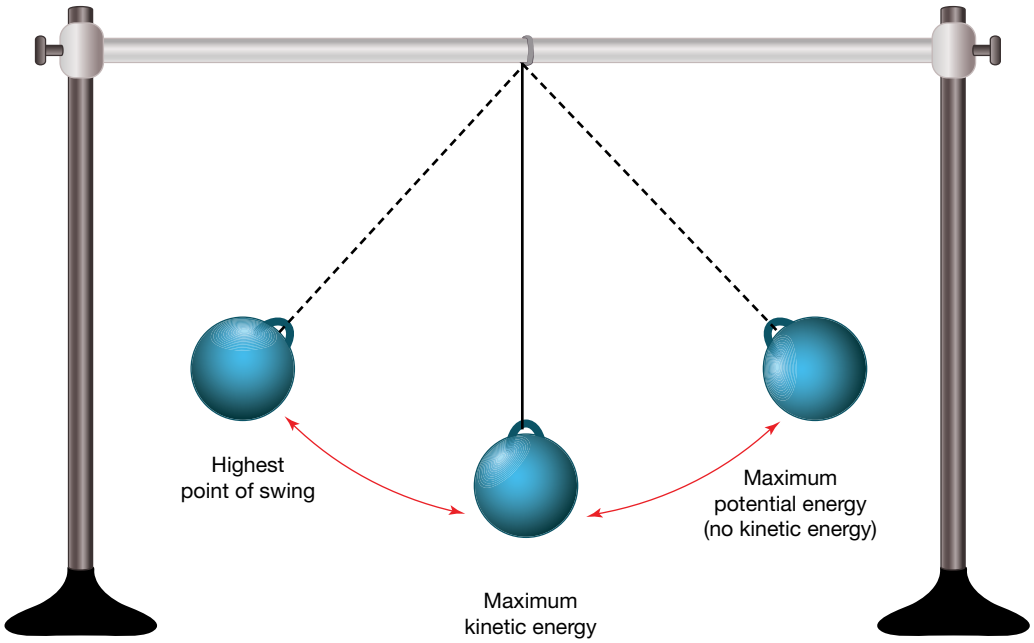

FIGURE 8.31 A pendulum is a good demonstration of conversion of energy between kinetic and gravitational potential energy.

eles-2740

DISCUSSION

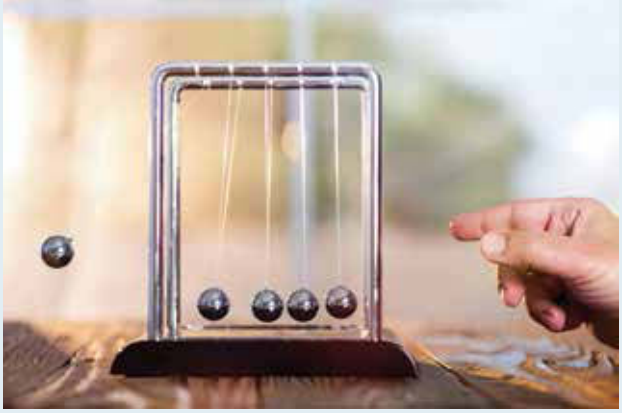

FIGURE 8.32 A Newton's cradle

A student collected a Newton's cradle, as shown in figure 8.32.

When one ball from one end is released, an equal and opposite reaction occurs and the other ball on the other end extends out. This is a highly efficient system, other than the small sound of balls hitting.

Would a Newton's cradle be able to continue this motion indefinitely? Discuss your response.

elog-0721

INVESTIGATION 8.8

Swing high, swing low

Aim

To investigate energy changes of a pendulum (a swing)

Materials

- swing
- partner

Method

1. Push a friend on a swing.
2. Carefully observe their motion, considering their speed of movement and their height at different periods of time.

Results

Construct a flowchart, including text descriptions like those shown in the illustration in figure 8.31 to show how the energy of your friend changes through one complete backwards and forwards swing.

Discussion

1. The initial kinetic energy of the person on the swing is zero. Where does the person's initial increase in kinetic energy come from?
2. In order to keep the person swinging up to the same height over and over again, you must continue to push. If energy is conserved, why do you need to continue to provide additional energy by pushing?
3. Design an investigation using a pendulum to show the change in kinetic energy and gravitational energy and how this can be affected by the length of the pendulum swing.

Conclusion

Summarise the findings from your investigation, linking back to your aim and the law of conservation of energy.

on Resources

eWorkbook	Conservation of energy (ewbk-6490)
Weblink	Exploring the conservation of energy — energy skate park
assesson	Additional automatically marked question sets

8.9 Exercise

learnON

To answer questions online and to receive **immediate feedback** and **sample responses** for every question, go to your learnON title at www.jacplus.com.au.

Select your pathway

LEVEL 1	LEVEL 2	LEVEL 3
Questions	Questions	Questions
1, 3	2, 5, 6, 7	4, 8, 9

Remember and understand

1. When you speed down a playground slide, the amount of kinetic energy that you gain on the way down is less than the amount of gravitational potential energy that you lose.
   a. Explain where the 'missing' energy goes.
   b. Describe what can be done to maximise the amount of your initial gravitational potential energy that is converted into your kinetic energy.
2. A girl on the trampoline is able to return to the same height after each bounce. Explain how this is achieved when the system of the girl and the trampoline is not really 100 per cent efficient.
3. Consider the kinetic energy of a tennis ball just before it bounces on a concrete surface.
   a. Explain what happens to the kinetic energy during the period of time when the ball is in contact with the ground.
   b. Explain what happens to the remaining energy in the ball as the ball bounces upwards.

Apply and analyse

4.

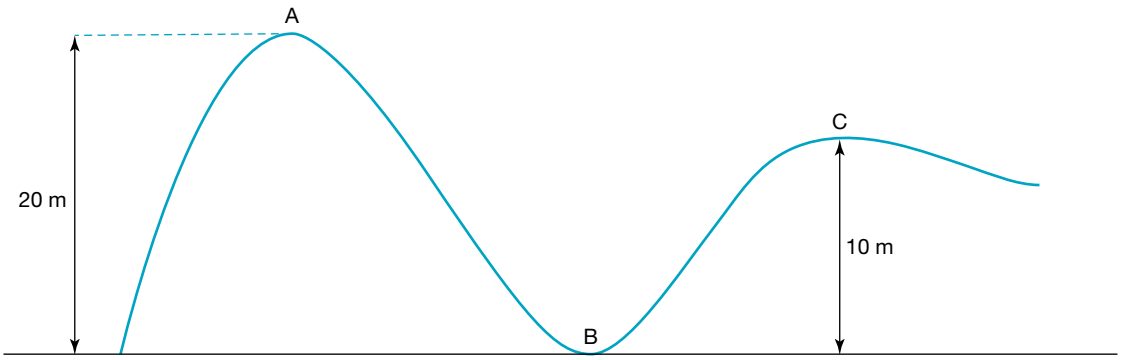

If energy is conserved, determine the gravitational potential and kinetic energy in terms of 'mg' at the following points of the rollercoaster shown in the figure.
   a. Point A
   b. Point B
   c. Point C

5. A 50 kg girl drops from a height of 1.0 m onto a trampoline.
   a. Calculate the weight of the girl. Assume that g = 9.8 N/kg.
   b. Calculate the amount of gravitational potential energy that has been lost by the girl at the instant she makes contact with the trampoline.
   c. Determine the girl's kinetic energy when she makes contact with the trampoline.
6. Calculate the efficiency of the bounce of a cricket ball dropped vertically onto a concrete floor from a height of 1.40 metres if it rebounds to a height of 35 cm.

Evaluate and create

7. Construct a clear diagram or poster that shows what happens to your gravitational potential energy during either a bungee jump or a rollercoaster ride.
8. SIS Design and build a device that uses the gravitational potential energy stored in a tennis ball (or another type of ball) to act as a simple timer. Explain how your system works even though it is not 100 per cent efficient. Evaluate the usefulness of your device.
9. SIS Fuel efficiency of vehicles is an important factor to consider when designing or buying a vehicle. Shown in the following table are some estimated data on the average number of kilometres a typical US car could travel on 1L of petrol over the years 1975 to 2020.

Year	km/L
1975	5
1980	8
1985	9
1990	8
1995	8
2000	8
2005	9
2010	10
2015	11
2020	13

   a. Present the data in an appropriate graphical form.
   b. Describe what the shape of your graph tells you about the changing fuel efficiency of vehicles over the last few decades.
   c. Research the ways engineers will have brought about the observed changes from part b.
   d. Suggest why the data suggests that pressure has been placed on manufacturers to change their designs over the years.

Fully worked solutions and sample responses are available in your digital formats.

8.10 Designing safety devices

LEARNING INTENTION

At the end of this subtopic you will be able to explain how forces and energy considerations are used to design safety devices. You will be able to describe how a series of safety devices in a car work to prevent harm.

8.10.1 Forces shaped our evolution

This topic has discussed how forces and energy govern the way an object accelerates.

For instance, human bones are incredibly strong, but also slightly flexible. This allows them to withstand the forces of impact from running or combat, both being important factors for our survival in the ancient past. Our bones have not evolved to withstand the forces involved in a typical high-speed collision, however, which is why they can be so deadly to us. When astronauts spend a long time in space, the reduced stress on their skeletons results in the bones becoming weaker. Regular physical exercise can go some way towards slowing the problem down, but if we are ever to go further out into the solar system, on journeys that may take years, we will have to find a way to overcome our biological limitations.

8.10.2 Forces shaped our technology

You may have heard of periods in human history such as the Stone Age, Bronze Age and Iron Age. In these periods, our technology was limited by the forces that the materials could withstand. In the past, the strength of stone blocks and later bricks limited the height of buildings. If a building was too tall, the lower levels would be under such massive forces that the blocks would crumble. Today's structures are built with materials that are strong and light, which allows us to construct enormous structures.

As for our vehicles, we have gone from simple carts to trains, aeroplanes, cars and rockets. We are now capable of producing enormous forces, propelling us to high velocities. It is no surprise that we must also design safety equipment into these vehicles, because when things go wrong, the forces and energy transferred to the occupants of the vehicle can be deadly.

In 1970, about 6 million vehicles were being driven on Australia's roads. During that year, 3798 people lost their lives in road accidents. Now about 17 million vehicles are on Australia's roads, yet the average number of lives lost each year in road accidents is fewer than 1400.

One of the key reasons for the reduction in the road toll is that the cars we drive today are safer than ever before. Cars are designed by engineers who use scientific knowledge and experimentation to make cars lighter, stronger and, most importantly, safer.

SCIENCE AS A HUMAN ENDEAVOUR: Safety devices

Car safety

Safety features such as seatbelts, collapsible steering wheels, padded dashboards, head restraints, airbags and crumple zones have to be tested by engineers before being introduced. The testing continues after introduction as car manufacturers strive to make cars even safer.

eles-2895

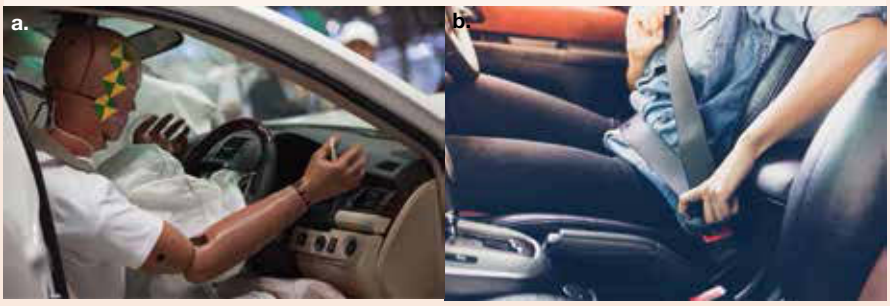

FIGURE 8.33 **a.** An airbag being tested by crash test dummies and **b.** seatbelts as important safety devices

Testing of safety features involves deliberately crashing cars with crash test dummies as occupants. The dummies are constructed to resemble the human body and numerous sensors are used to detect and measure the effects of a collision.

Before real crash testing takes place, engineers use computer modelling to simulate crashes with virtual cars.

The effect of inertia

Most deaths and serious injuries in road accidents are caused when the occupants collide with the interior of the vehicle or are thrown from the vehicle. In a head-on collision the vehicle stops suddenly. However, unrestrained occupants continue to move at the pre-collision velocity of the vehicle until they collide with the steering wheel, dashboard or windscreen. Seatbelts provide an immediate force on the occupants so that they don't continue moving forwards. Front airbags reduce injuries caused by collisions between the upper body (which is still moving) and the steering wheel, dashboard or windscreen.

FIGURE 8.34 This inertia reel seatbelt is shown in the locked position. If rapid deceleration occurs, the small pendulum is able to swing forward with the inertia of the vehicle and lock the reel holding the seatbelt, preventing the passenger from moving forward.

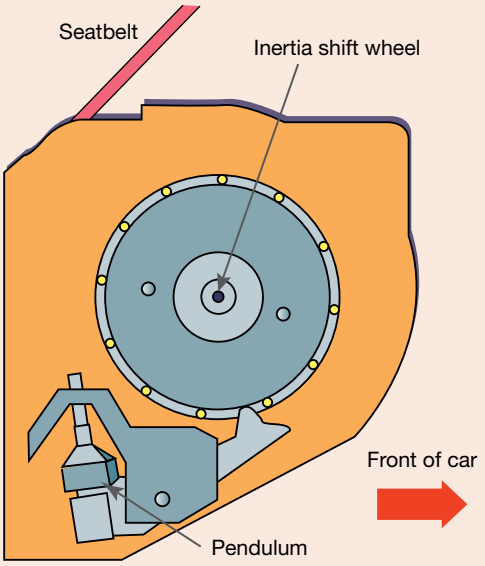

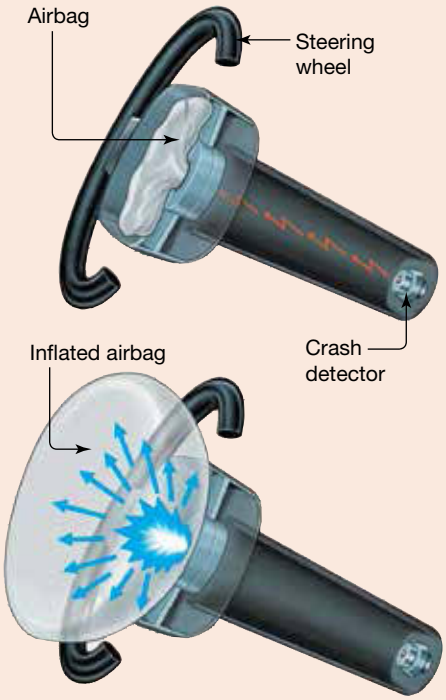

FIGURE 8.35 How airbags inflate

Side airbags are becoming more common. They protect occupants in the event of a side-on collision. More recent airbag technology measures the size of the impact and delays inflation until just the right moment. These improvements are the direct result of computer modelling and real crash testing.

Head restraints on seats reduce neck and spinal injuries, especially in a vehicle that is struck from behind by another vehicle. An impact from the rear pushes a vehicle forwards suddenly. Your body is pushed forwards by your seat. However, without a head restraint, your head remains where it was. The sudden strain on your neck can cause serious spinal injuries. Neck injuries caused this way are often referred to as whiplash injuries. Some new cars have head restraints that automatically move forward and up when a collision occurs.

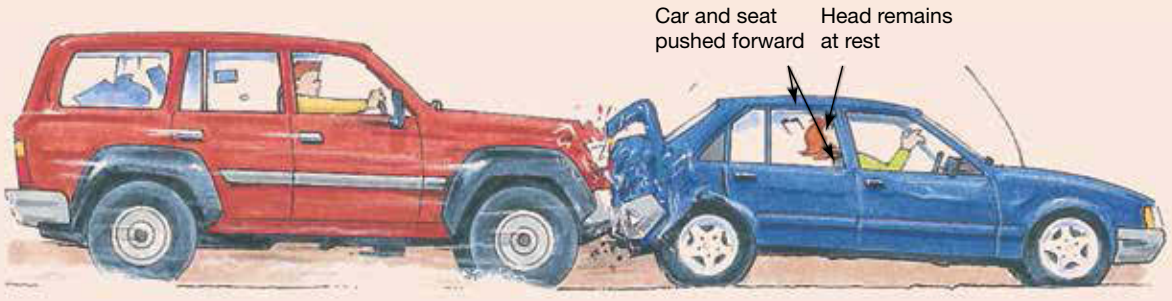

FIGURE 8.36 A stationary car is struck from behind by another vehicle. Without a head restraint, your head remains at rest until pulled forwards by your neck.

The zone defence

The occupants of a car sit in a very strong and rigid protection zone designed to prevent outside objects (including the car's engine, other cars and tree trunks) from entering the passenger 'cell' and causing injuries during a collision. The roof panel is supported by strong pillars to make it less likely to be crushed.

The rigid passenger cell is flanked by **crumple zones** at the front and rear of the vehicle (see figure 8.37). These zones are deliberately designed to crumple, absorbing and spreading much of the energy transferred to the vehicle during a collision. As a result, less energy is transferred to the protection zone carrying the occupants, reducing the chance of injuries. The crumple zone also allows the vehicle to stop more gradually. Without a crumple zone, the vehicle would stop more suddenly and perhaps even rebound. Occupants would make contact with the interior at a greater speed, and the chance of serious injury or death would be greater.

ewbk-6492

int-8152

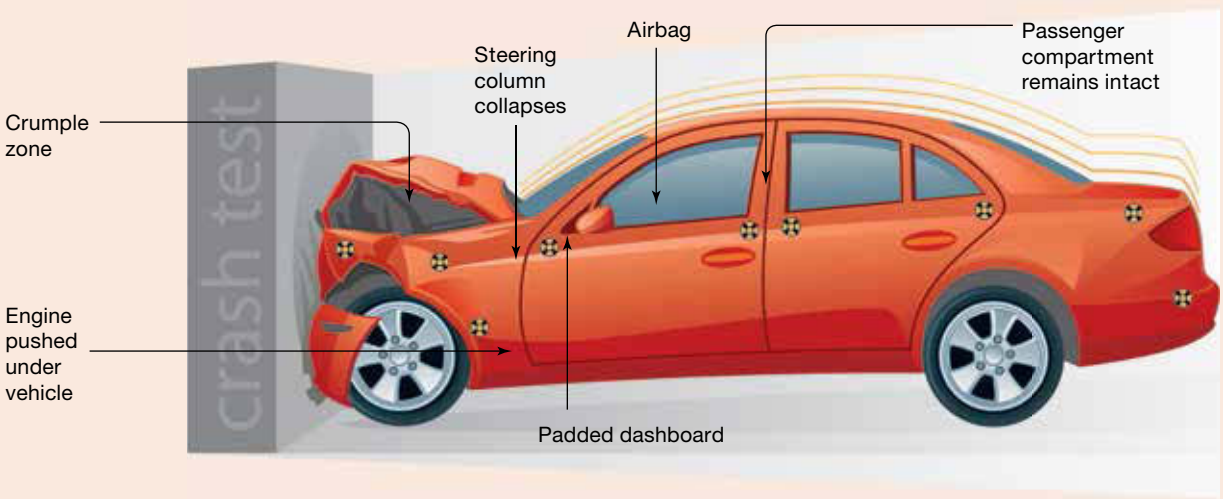

FIGURE 8.37 Car safety features employed in a frontal collision

DISCUSSION

Discuss the safety features in cars. What other features do you think should be incorporated for safety? How do these compare to other transport devices such as buses, trains and motorcycles?

crumple zones zones in motor vehicles that are deliberately designed to crumple, absorbing and spreading much of the energy transferred to the vehicle during collision

on Resources

Interactivities How an airbag works (int-5896)
Car safety features employed in a frontal collision (int-5895)

Weblink Car safety — RACV

assesson Additional automatically marked question sets

8.10 Exercise

learnON

To answer questions online and to receive **immediate feedback** and **sample responses** for every question, go to your learnON title at www.jacplus.com.au.

Select your pathway

LEVEL 1	LEVEL 2	LEVEL 3
Questions	Questions	Questions
1, 4, 5	2, 6, 8	3, 7, 9

Remember and understand

1. List six safety features that are designed to make cars safer in the event of a collision.
2. Explain how engineers test vehicle safety features to make sure that they do what they are designed to do.
3. Explain, using Newton's laws of motion, what happens to the motion of an unrestrained occupant when a car suddenly stops because it has collided head-on with another car or object.
4. Describe how each of the following features protect occupants during a collision.
   a. Seatbelts
   b. Airbags
   c. Head restraints
5. What are crumple zones, and how do they protect the occupants of a vehicle during a collision?

Apply and analyse

6. Explain why it is important that there is a strong and rigid zone between the two crumple zones of a car.
7. SIS The safety features described in this subtopic are designed to reduce the chances of serious injury or death when a collision takes place. Scientists and engineers have designed many other safety features in cars and other vehicles that reduce the chances of a collision actually taking place. Brainstorm these features and complete a table like the following. Some examples are included to help you get started.

TABLE Safety features designed to prevent collisions

Feature	How the feature works
Tyre tread	Increases friction and makes steering and braking more reliable, especially in wet weather. The tread even pushes water out from beneath the tyre when the road is wet.
Windscreen wipers	Keep the windscreen clear to ensure good visibility for the driver.
Speed alarm	The driver selects a maximum speed. If that speed is exceeded an alarm sounds, warning the driver to slow down.

Evaluate and create

8. SIS Use the internet to research and report on the following.
   a. How anti-lock brake systems (ABS) make braking in an emergency situation safer
   b. The benefits of electronic stability control (ESC)
9. SIS Collect two or more advertising brochures for recently manufactured passenger vehicles, then complete the following tasks.
   a. Outline the features of the cars that relate to the safety of the occupants of the vehicle.
   b. List the claims made about the safety features of the cars that do not make reference to scientific evidence.
   c. Comment on missing scientific evidence that you would want to see included to support claims made in the brochures.

Fully worked solutions and sample responses are available in your digital formats.

8.11 Thinking tools — Cycle maps

8.11.1 Tell me

What is a cycle map?

A cycle map is also known as a cycle chart or cyclical map. It is a type of graphic organiser and flowchart that shows events in a repeating cycle, showing how different events are related to each other.

Why use cycle maps?

Cycle diagrams have no beginning and no end because they illustrate continually repeating processes, and so help show a sequence of events.

The ability to show a repeating process is helpful. Consider, for example, the Law of Conservation of Energy. This has no beginning and end because the energy is transferred from one form to another.

This makes cycle maps preferable in many situation to diagrams such as storyboards, which can show similar concepts, but do not tend to show them as a repeating process.

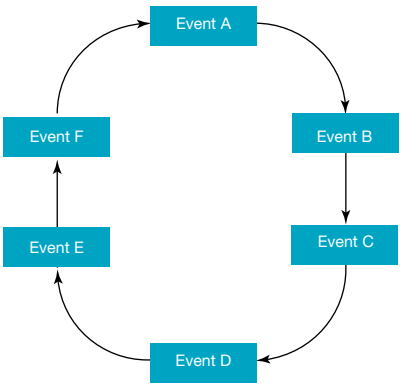

FIGURE 8.38 A typical circle map

8.11.2 Show me

In order to create a cycle map you should:

1. List actions or steps that are relevant to a particular cycle on small pieces of paper.
2. Order your pieces of paper and then position the steps in a circle.
3. Review your cycle — are steps in the wrong order, missing or irrelevant? If so, make changes.
4. Write your cycle with each step placed in a box and join the boxes using arrows.

Figure 8.39 shows an example cycle map illustrating the motion of a rollercoaster.

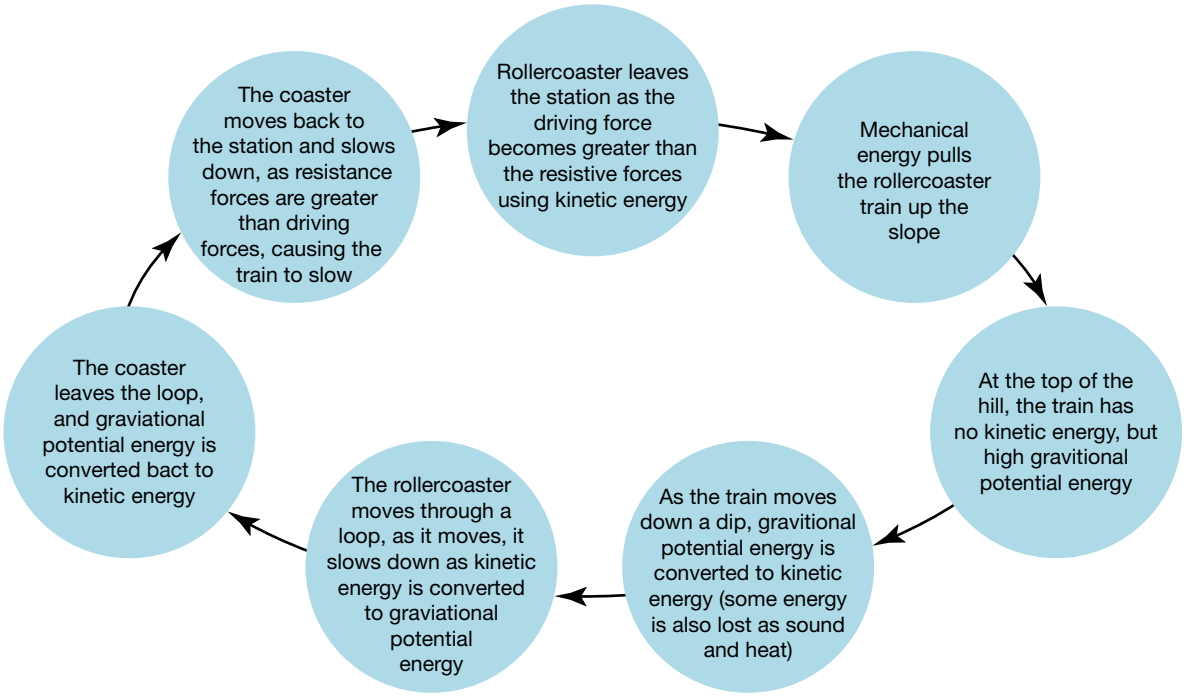

FIGURE 8.39 A cycle map illustrating the motion of a rollercoaster

8.11.3 Let me do it

8.11 ACTIVITIES

1.

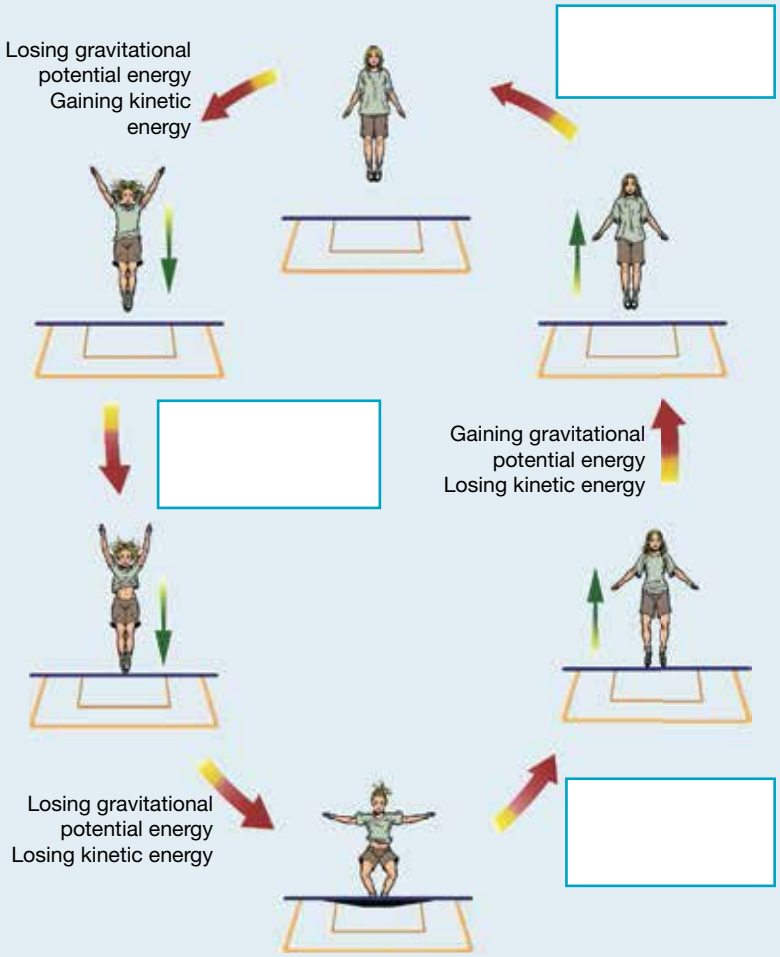

The cycle map provided represents the motion of a girl on a trampoline. The vertical arrows represent the direction of motion of the girl.
   a. Some of the boxes describing the energy changes that are taking place are empty. Copy the cycle map and complete it by describing the missing energy changes.
   b. During which stage (or stages) of the cycle is the girl doing the following?
      i. Accelerating upwards
      ii. Accelerating downwards
      iii. Decelerating
      iv. Moving with zero velocity
   c. During which stage (or stages) of the trampoline cycle is the net force acting on the girl the following?
      i. Up
      ii. Down
   d. During which stages of the trampoline cycle is the force of gravity acting on the girl?
   e. What is happening to the energy lost by the girl after coming into contact with the trampoline?

2. Construct a cycle map that describes the energy changes that take place when a tennis ball is dropped from a height and is allowed to bounce several times.

Fully worked solutions and sample responses are available in your digital formats.

8.12 Project — Rock and rollercoaster

8.12.1 Scenario

Many psychologists think that the reason rollercoasters are so popular is tied up with the 'rush' that follows stimulation of the fear response. When exposed to the combination of speed, noise, high hills, twists, loops and steep descents of the ride, our brains tell us that some element of threat or danger is present. This triggers our 'fight or flight' instinct, sending adrenaline coursing through our bodies in a way that many people find very stimulating. Of course, some of us just throw up rather than finding it fun!

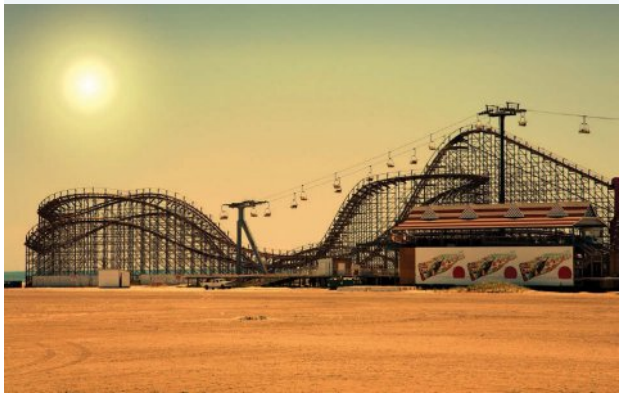

FIGURE 8.40 Designing rollercoasters relies on an understanding of forces, energy and motion.

Thrill-ride engineers say that the aim of a good ride is to provide a simulation of danger without actually putting people at risk. By manipulating the characteristics of gravity, periodic motion and speed, these engineers use physics to trick the body into thinking that it is in a lot more trouble than it really is. But the line between a ride that thrills and a ride that kills is a very narrow one, and the structural and mechanical engineers who design and build these rides must test their designs rigorously by using computer models or even physical models before the first steel rail leaves the factory! So how would you, as part of a team of rollercoaster engineers working at the new theme park, design a rollercoaster that was high on the thrill but zilch on the kill?

8.12.2 Your task

- Use your knowledge of physics and forces to design and build a model rollercoaster that has a set length and includes a minimum number of loops, hills and turns. Your design will also include a rollercoaster car that will travel along the length of the track. In order for the design to be considered successfully tested, your car must be able to travel the length of the track and then be brought to rest within the last 50 cm without derailing.
- Draw a plan or diagram of your rollercoaster identifying the positions and types of components used — hill, turn, twist or loop — and the points at which the car has the highest and lowest values of kinetic energy and gravitational potential energy.
- Finally, set up a blog that includes:
  (a) a summary of how the kinetic energy and gravitational potential energy values change over the course length
  (b) a log describing the development, building and testing of your rollercoaster and its different sections, including the method used to bring the car to a safe stop at the end
  (c) your drawing or plan of your completed rollercoaster
  (d) video footage of your rollercoaster in action from start to finish.

on Resources

ProjectsPLUS Rock'n'rollercoaster (pro-0116)

8.13 Review

Access your topic review eWorkbooks

Topic review level 1	Topic review Level 2	Topic review Level 3
ewbk-6461	ewbk-6463	ewbk-6465

on Resources

8.13.1 Summary

Average speed, distance and time

- Speed is a measure of the rate at which an object moves over a distance.
- Speed can be calculated using the formula $v = \frac{d}{t}$, where v is the speed, d is the distance travelled and t is the time.
- Speed is a scalar quantity and only has a size or magnitude.
- Displacement is the change in position of an object. It is a vector quantity, and so has both magnitude and direction. It can be calculated using $\Delta \boldsymbol{x}$ = final position − initial position = $\boldsymbol{x}_2 - \boldsymbol{x}_1$.
- Velocity is a measure of the change in position (displacement) and can be calculated using $\boldsymbol{v} = \frac{\Delta \boldsymbol{x}}{t}$, where $\boldsymbol{v}$ is the velocity, $\Delta \boldsymbol{x}$ is the displacement (change in position) and t is the time. Velocity is a vector quantity and has both magnitude and direction.

Measuring speed

- Various devices to measure speed include ticker timers, motion detectors, speedometers, GPS, radar guns, laser guns and digitector.

Acceleration and changes in velocity

- Acceleration is a measure of the rate at which an object changes velocity.
- Acceleration is a vector quantity and has both magnitude and direction.
- This can be calculated as $\boldsymbol{a} = \frac{\Delta \boldsymbol{v}}{t}$, where $\boldsymbol{a}$ is the acceleration, $\Delta \boldsymbol{v}$ is the change in velocity (final velocity – initial velocity) and t is the time.
- Deceleration means acceleration in the opposite direction to velocity resulting in a reduction of speed.

Forces and Newton's First Law of Motion

- A force is simply an interaction between two objects. It is a vector quantity and is measured in newtons (N).
- Newton's First Law of Motion states that an object will remain at rest, or will not change its speed or direction, unless it is acted upon by an outside, unbalanced force.
- Newton's first law is also known as the law of inertia. Inertia is the property of objects that makes them resist changes in their motion.
- Weight is the force of gravitational attraction on an object towards a huge body such as a planet. It is a vector quality and is measured in newtons (N).
- The weight or force due to gravity of any object can be calculated using $\boldsymbol{F}_g = m\boldsymbol{g}$, where $\boldsymbol{F}_g$ is the force due to gravity, m is the mass of the object and $\boldsymbol{g}$ is the gravitational field strength.

Newton's Second Law of Motion

- Newton's Second Law of Motion states that the acceleration of an object depends on the size of the net force and the mass of the object.
- This can be shown through the formula $\boldsymbol{F}_{net} = m\boldsymbol{a}$, where $\boldsymbol{F}_{net}$, is the net force, m is the mass of an object and $\boldsymbol{a}$ is the acceleration.

Newton's Third Law of Motion

- Newton's Third Law of Motion states that for every action there is an equal and opposite reaction. That is, when an object applies a force to a second object, the second object applies an equal and opposite force to the first object.
- The individual forces act on two different objects to cause different accelerations according to Newton's second law.

Work and energy

- Energy is the capacity to do work. That means that energy has the ability to make things move.
- Energy can be potential energy (stored energy) or kinetic energy (energy associated with movement).
- Energy can be transferred to an object by doing work on it. Doing work on an object can also convert the energy an object possesses from one form to another. This can be calculated as $W = \Delta E$
- Energy and work both are scalar quantities and are measured in joules (J).
- Kinetic energy is energy due to motion of an object and can be calculated using $E_k = \frac{1}{2}m\boldsymbol{v}^2$, where E_k is the kinetic energy (in J), m is the mass (in kg) and $\boldsymbol{v}$ is the velocity of an object (in m/s).
- Gravitational potential energy is the amount of energy available to an object by the virtue of its position and can be calculated using $E_g = m\boldsymbol{g}\Delta h$, where E_g is the gravitational potential energy (in J), m is the mass (in kg), $\boldsymbol{g}$ is the gravitational field strength (in N/kg) and Δh is the change in height or position (in m).

Conservation of energy

- Whenever work is done, energy is transferred to another object or converted into another form of energy. Energy cannot be created or destroyed.
- The efficiency of a system is the fraction of energy supplied to a device as useful energy. It can be calculated as efficiency $= \frac{\text{useful energy output}}{\text{energy input}} \times 100\%$.

Designing safety devices

- It is vital to consider forces and energy when designing various technologies particularly around safety.
- The use of seatbelts, crumple zones and airbags in cars are all vital, preventing us from colliding with objects such as the windshield.
- Crumple zones at the front and back of cars are deliberately designed to crumple, absorbing and spreading much of the energy transferred to the vehicle during a collision.

8.13.2 Key terms

acceleration rate of change in velocity

action a force

average speed total distance travelled divided by time taken

chemical potential energy energy present in all substances as a result of the electrical forces that hold atoms together

crumple zones zones in motor vehicles that are deliberately designed to crumple, absorbing and spreading much of the energy transferred to the vehicle during collision

deceleration a decrease in speed or velocity, where acceleration is in the opposite direction to velocity

displacement the change in position of an object (from the start to end position)

Doppler effect observed change in frequency of a wave when the wave source and observer are moving in relation to each other

efficiency the fraction of energy supplied to a device as useful energy

elastic potential energy the potential energy stored in a stretched or compressed object or substance

electrical potential energy energy present in objects or groups of objects in which positively and negatively charged particles are separated

energy the capacity of an object or a substance to do work

force a push, pull or twist applied to one object by another, measured in newtons (N)

frequency the number of waves or pulses passing a single location in one second

global positioning system (GPS) device that uses radio signals from satellites orbiting the Earth to accurately map the position of a vehicle or individual

gravitational potential energy energy stored due to the height of an object above a base level

inertia property of objects that makes them resist changes in their motion

instantaneous speed speed at any particular instant of time

kinetic energy energy due to the motion of an object

Law of Conservation of Energy law that states that energy cannot be created or destroyed

light gates gates used to measure the speed of an object using a timer and a detector

magnetic field area where a magnetic force is experienced

magnitude size

mass the amount of matter in an object

net force the net (total or resultant) force of two or more forces acting on an object

newton unit of force defined as the force required to provide a mass of 1 kg with an acceleration of 1 m/s^2

Newton's First Law of Motion law that states that an object remains at rest or continues to move with the same speed in the same direction unless acted on by an outside, unbalanced force

Newton's Second Law of Motion law that states that the acceleration of an object is equal to the total force on the object divided by its mass

Newton's Third Law of Motion law that states that for every action, there is an equal and opposite reaction

nuclear energy the energy stored at the centre of atoms, the tiny particles that make up all substances

position the location of an object

potential energy energy that is stored due to the position or state of an object

rate how a physical quantity changes with respect to time

reaction force acting in response to another force

scalar quantity any quantity that is described by a magnitude, but no direction

sonic motion detector device that sends out pulses of ultrasound at a frequency of about 40 kHz and then detects the reflected pulses from the moving object

speed a measure of the rate at which an object moves over a distance

thrust forward push

vector quantity any quantity that is described by both magnitude and direction

velocity a measure of rate of change in position, with respect to time, described by a magnitude and direction

weight the force due to gravity on an object

work transfer in energy that occurs when a force moves an object in the direction of the force

on Resources

Digital document	Key terms glossary (doc-35044)
eWorkbooks	Study checklist (ewbk-6467) Literacy builder (ewbk-6468) Crossword (ewbk-6470) Word search (ewbk-6472)
Practical investigation eLogbook	Topic 8 Practical investigation eLogbook (elog-0705)

8.13 Exercise

learnON

To answer questions online and to receive **immediate feedback** and **sample responses** for every question, go to your learnON title at www.jacplus.com.au.

Select your pathway

LEVEL 1	LEVEL 2	LEVEL 3
Questions	Questions	Questions
1, 2, 5, 6, 10, 11, 17	3, 7, 8, 13, 14, 15, 18	4, 9, 12, 16, 19, 20

Remember and understand

1. The following table provides information about four laps completed by one of the drivers in an Australian Formula One Grand Prix. The distance covered during one complete circuit of the course is 5.3 km.
   a. Copy and complete the table.

TABLE The speeds in various laps of a Formula One race

Lap no.	Time (s)	Average speed (m/s)	Average speed (km/h)
5	90		
15		60	216
25	110		
35	92	57.6	

   b. Suggest two likely reasons for the lower average speed during lap 25.
2. Complete these statements about Newton's laws of motion.
   a. An object remains at rest, or will not change its speed or direction, unless …
   b. When an unbalanced force acts on an object, the mass of an object affects …
   c. For every action, there is …
3. Explain why the following statement is false: *A car travelling along a straight road at constant speed has no forces acting on it.*
4. Explain in terms of Newton's First Law of Motion why it is dangerous to have loose objects inside a moving car.
5. Explain the difference between the following terms.
   a. Velocity and speed
   b. Distance and displacement
   c. Gravitational potential energy and potential energy
   d. Energy and work
   e. Reaction and action
6. State if each of the following is true or false. Justify any false responses.
   a. Energy can be created but never destroyed.
   b. Energy can be transferred from one object to another.
   c. Energy can be transformed from one type to another.
   d. Energy cannot be stored.
   e. Energy is measured in joules.

Apply and analyse

7. List the energy changes that take place as a tennis ball dropped from a height of 2 m does the following.
   a. Falls towards the ground
   b. Is in contact with the ground
   c. Rebounds upwards through the air
8. List the forces acting on the tennis ball described in question 7 while it is doing the following.
   a. Moving through the air
   b. In contact with the ground

9.

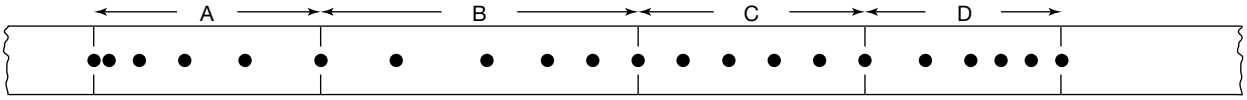

SIS The following figure shows part of the ticker tape record of the motion of a toy car as it is pushed along a table. As the tape moves through the ticker timer, a new black dot is produced every fiftieth of a second (0.02 s). The ticker tape has been divided into four equal time intervals labelled A, B, C and D. The distance from the start of interval A to the end of interval D is 12.8 cm.

   a. During which time intervals is the speed of the toy car:
      i. increasing?
      ii. decreasing?
   b. During which of the four time intervals is the following occurring?
      i. The speed of the toy car is constant.
      ii. The acceleration of the toy car is constant.
   c. During which of the four intervals was the total force acting on the toy car zero?
   d. During which of the four intervals was the unbalanced force acting on the toy car in the same direction as the car was moving?
   e. What period of time is represented by each of the four time intervals? Express your answer in decimal form.
   f. What is the average speed during the entire time interval represented by the ticker tape?
10. Two people push on a table. The first person exerts a force of 60 N down on the table. The second person exerts a 30 N force upwards on the table. What is the net force acting on the table? What is the direction of this force?
11. Where is more work being done — the work a body-builder does on an 60 kg barbell while holding it above her head or the work a student does on a 50 g pen while writing the answer to this question? Explain your answer.
12. An object is launched into space. It has a mass of 60 kg on the surface of the Earth. Calculate the following.
   a. The mass of the object if the object lands on Jupiter
   b. The weight of the object on Jupiter
   Note: Jupiter's force of gravity is 24.8 m/s^2.
13. A person is at a tenpin bowling alley and preparing to bowl. She is holding the ball 1.2 metres high. The bowling ball has a mass of 5.5 kilograms. Determine the gravitational potential energy of this ball.
14. Use Newton's second law to answer the following.
   a. A 1400 kg car accelerates at 3 m/s^2. Calculate the size of the net force needed to cause this acceleration.
   b. A net force of 160 N causes an object to accelerate at 2 m/s^2. Determine the object's mass.
   c. A net force of 210 N acts on a mass of 70 kg. Calculate its acceleration.
15. A hare and a tortoise decide to have a race along a straight 100-metre stretch of highway. They both head due north. However, at the 80-metre mark, the hare realises that he dropped his phone at the 20-metre mark. He dashes back, grabs his phone and resumes the race, arriving at the finishing line at the same time as the tortoise. Calculate the following.
   a. The displacement of the hare during the entire race
   b. The distance travelled by the hare during the race
   c. The distance travelled by the tortoise during the race
   d. The displacement of the hare during his return to collect his phone

Evaluate and create

16. Many older people who drove cars more than 50 years ago make the comment, 'They don't make them like they used to' in discussions about crumple zones. They describe how older cars were stronger and tougher, and therefore safer. Write a letter to a person who has made such a statement explaining why it is better that 'they don't make them like they used to'. Include three main arguments in your response.
17. By increasing the time over which a collision occurs, the force of the impact on a car and its passengers can be decreased. List and describe three safety features of a car that decrease the force of impact in this way. Draw a diagram to show these features.

18.

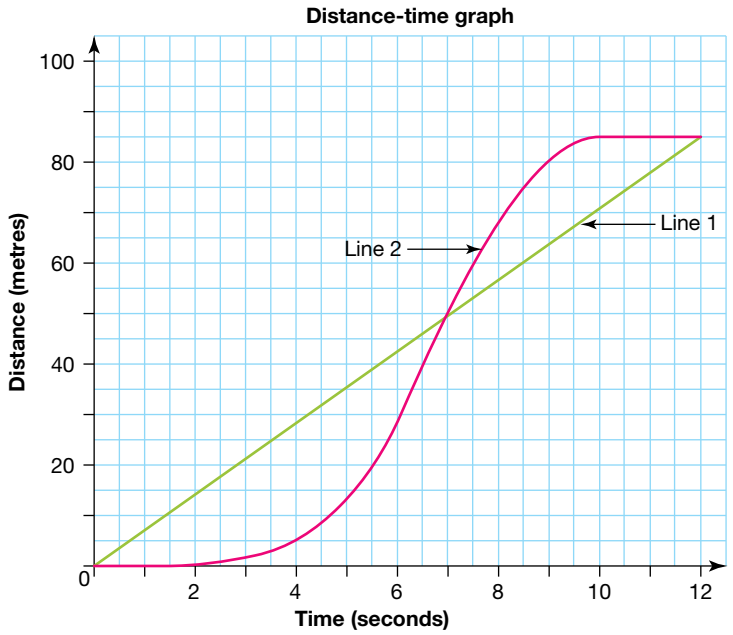

Use the information given in the graph provided to answer the following questions.

a. Describe the journey of an individual whose distance and time is shown by line 1.
b. Calculate the average speed for each of the journeys the lines represent.
c. Explain the difference between lines 1 and 2.

19.

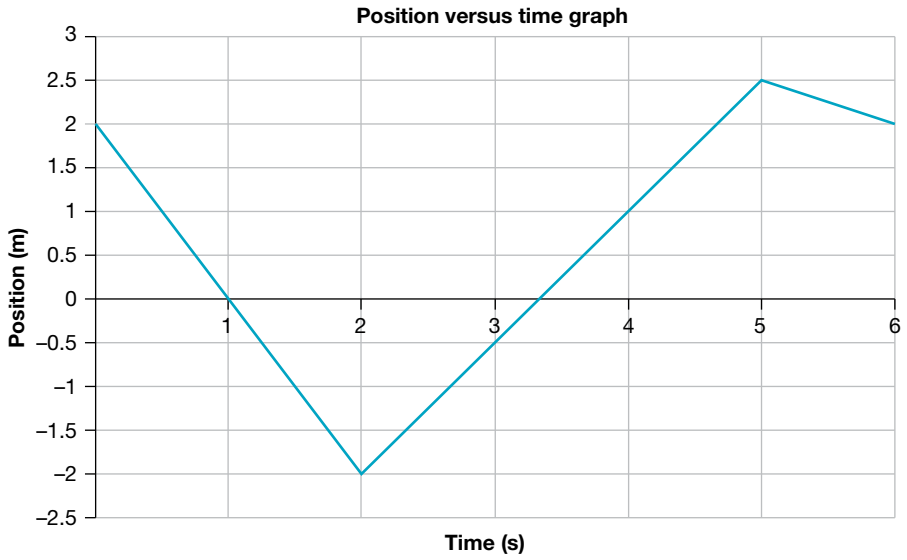

SIS Carefully examine the following position-time graph, which shows the position of an individual. Note that the positive values represent points to the east of a person's house, and negative values represent points west of the house.

a. Describe the journey of the individual in this graph.
b. Determine the total distance the individual travelled.
c. Calculate the average speed of the individual over the journey.
d. Calculate the average velocity of the individual over the journey.
e. Calculate the velocity of the individual between the following times.
   i. 0 and 1 seconds
   ii. 2 and 4 seconds
   iii. 5 and 6 seconds
f. At what point of the journey was the magnitude of the speed the greatest?
g. Is the individual accelerating at all between 2 and 5 seconds? Justify your response.

20. SIS A student wishes to conduct an experiment showing the acceleration of a ball as it moves down a slope.
   a. State a hypothesis for this investigation
   b. Write a clear reproducible method that allows for this hypothesis to be tested.
   c. Draw an outline of a graph that shows expected results for the following.
      i. Position versus time
      ii. Velocity versus time
      iii. Acceleration versus time

Fully worked solutions and sample responses are available in your digital formats.

on Resources

eWorkbook Reflection (ewbk-3038)

teachon

Test maker
Create customised assessments from our extensive range of questions, including teacher-quarantined questions.
Access the assignments section in learnON to begin creating and assigning assessments to students.

RESOURCE SUMMARY

on Resources

Below is a full list of **rich resources** available online for this topic. These resources are designed to bring ideas to life, to promote deep and lasting learning and to support the different learning needs of each individual.

8.1 Overview

eWorkbooks
- Topic 8 eWorkbook (ewbk-6456)
- Student learning matrix (ewbk-6460)
- Starter activity (ewbk-6458)

Video eLesson
- The fastest and most popular rollercoaster in the Netherlands (eles-2734)

Practical investigation eLogbook
- Topic 8 Practical investigation eLogbook (elog-0705)

8.2 Average speed, distance and time

eWorkbook
- Speed and velocity (ewbk-6474)

Weblink
- Adding vectors

8.3 Measuring speed

eWorkbook
- Ticker tapes (ewbk-6476)

Practical investigation eLogbook
- Investigation 8.1: Ticker timer tapes (elog-0707)

Weblink
- How do radar guns work?

8.4 Acceleration and changes in velocity

eWorkbook
- Acceleration (ewbk-6478)

Video eLesson
- Drag racing (eles-2735)

Practical investigation eLogbook
- Investigation 8.2: Drag strips (elog-0709)

8.5 Forces and Newton's First Law of Motion

eWorkbooks
- Force and gravity (ewbk-6580)
- Labelling the forces acting on a plane (ewbk-6482)
- Inertia and motion (ewbk-6484)

Video eLessons
- Science demonstrations (eles-1076)
- Newton's laws (eles-0036)
- Inertia (eles-2736)

Interactivities
- Newton's laws (int-0055)
- Labelling the forces acting on a plane (int-8151)
- Net force (int-5894)

Practical investigation eLogbook
- Investigation 8.3: Forces on cars (elog-0711)

Weblink
- Forces and motion

8.6 Newton's Second Law of Motion

eWorkbook
- Newton's second law (ewbk-6486)

Video eLesson
- The Space Shuttle (eles-2737)

Practical investigation eLogbook
- Investigation 8.4: Force, mass and acceleration (elog-0713)

8.7 Newton's Third Law of Motion

eWorkbook
- Newton's third law (ewbk-6488)

Video eLessons
- Newton's third law (eles-2892)
- Acceleration (eles-2893)

Practical investigation eLogbooks
- Investigation 8.5: Just a lot of hot air (elog-0715)
- Investigation 8.6: Balloon rocket (elog-0717)

8.8 Work and energy

Video eLessons
- Elastic potential energy (eles-2739)
- Applying force to an object (eles-2738)

8.9 Conservation of energy

eWorkbook
- Conservation of energy (ewbk-6490)

Video eLesson
- A Newton's cradle (eles-2740)

Practical investigation eLogbooks
- Investigation 8.7: Follow the bouncing ball (elog-0719)
- Investigation 8.8: Swing high, swing low (elog-0721)

Weblink
- Exploring the conservation of energy — energy skate park

8.10 Designing safety devices

eWorkbook
- Labelling the safety equipment of a car (ewbk-6492)

Video eLesson
- Virtual crash test dummies (eles-2895)

Interactivities
- How an airbag works (int-5896)
- Car safety features employed in a frontal collision (int-5895)
- Labelling the safety equipment of a car (int-8152)

Weblink
- Car safety — RACV

8.12 Project — Rock and rollercoaster

ProjectsPLUS
- Rock'n'rollercoaster (pro-0116)

8.13 Review

Digital document
- Key terms glossary (doc-35044)

eWorkbooks
- Topic review Level 1 (ewbk-6461)
- Topic review Level 2 (ewbk-6463)
- Topic review Level 3 (ewbk-6465)
- Study checklist (ewbk-6467)
- Literacy builder (ewbk-6468)
- Crossword (ewbk-6470)
- Word search (ewbk-6472)
- Reflection (ewbk-3038)

Practical investigation eLogbook
- Topic 8 Practical investigation eLogbook (elog-0705)

To access these online resources, log on to **www.jacplus.com.au.**

9 Science quests

LEARNING SEQUENCE

online only

9.1 Overview
9.2 Endless possibilities
9.3 From superheroes to super science
9.4 The nanoworld
9.5 Stem cells
9.6 Moving to Mars
9.7 The science quest continues
9.8 Review

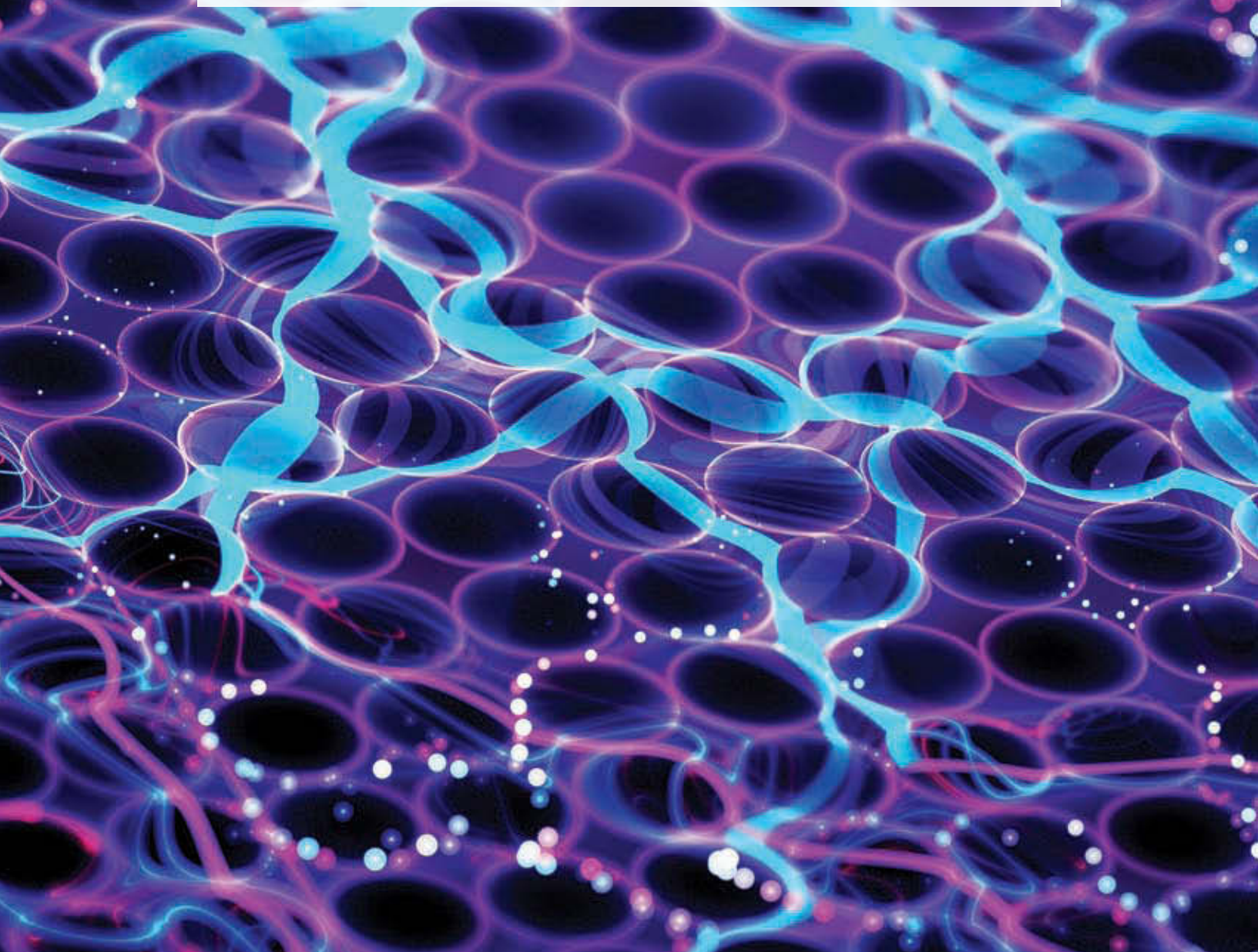

9.1 Overview

Numerous **videos** and **interactivities** are embedded just where you need them, at the point of learning, in your learnON title at www.jacplus.com.au. They will help you to learn the content and concepts covered in this topic.

9.1.1 Introduction

The future of science has never been so exciting. From invisibility cloaks to the search for extraterrestrial intelligence and a Facebook for genes, the possibilities of what science can do is endless. At the recent Technology Horizons Program conference on the 'Future of Science' these were just a few of the topics that were discussed. More than a dozen scientists from top American universities such as University of California Berkeley and Stanford University, along with many researchers from the private sector came together to share the latest and edgiest trends emerging in science today.

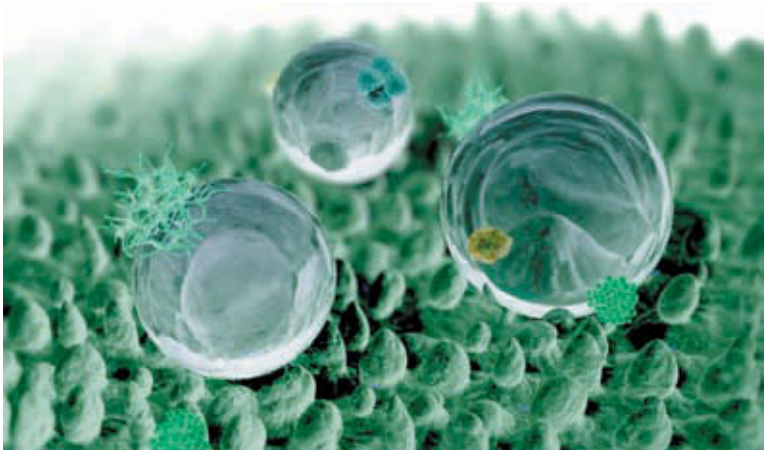

FIGURE 9.1 Water droplets on a self-cleaning material

As technological and scientific knowledge and understanding increases, the way that science is done is changing in unimaginable ways. Once the domain of academic researchers, now large organisations, communities and even individuals are becoming involved in the scientific process, opening up doors for new materials, services and products. Basically, whoever has passion, drive and motivation will thrive in this new area of science, resulting in a multitude of new opportunities and improvements to the quality of life as well as a deeper understanding of our universe and our engagement in it. These developments emerge from a new playing field in science that shifts the focus to openness, collaboration and increased citizen engagement, making science a more social phenomenon.

Take a look at figure 9.1 as an example. What do the spheres look like? Believe it or not, this image is just one of the innovative applications in science that are becoming commonplace. The green background is a synthetic surface that is self-cleaning. The crystal-like balls are spheres of water droplets. The water droplets help the material to self-clean by adhering to the dirt particles on the material. As the water rolls off under the influence of gravity, it takes the dirt with it, keeping the material clean. Can you think of some examples where this technology might be useful?

on Resources

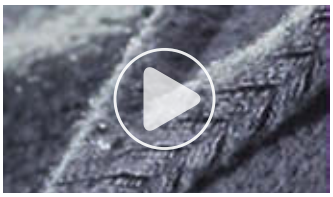

Video eLesson Nanocoating (eles-4185)

Self-cleaning clothes that repel water and dirt are no longer a science-fiction fantasy, but a reality. This material has been created using a process known as nanocoating.

Watch this video to observe what happens when water is dropped on the self-learning material.

9.1.2 Think about science quests

1. Do we see any devices today that were predicted in movies in the past even though they had not yet been invented?
2. What do you think nanotechnology is and what is it used for?
3. Could artificial intelligence replace jobs in the medical field in the future?
4. What is the relationship between the Incredible Hulk, nanotechnology and gamma radiation?
5. What sorts of spiders might be crawling inside your body in the future?
6. Do you have music in your genes?
7. How can killer tomatoes protect you from disease?

9.1.3 Science inquiry

Moving towards immortality

Currently, the maximum human lifespan lies at about 115 years. In the world today, it is estimated that between 150 and 600 living people qualify as being supercentenarians (they have reached the age of 110). In the future, humans may be able to live past this. What are some ways to extend our lifespan?

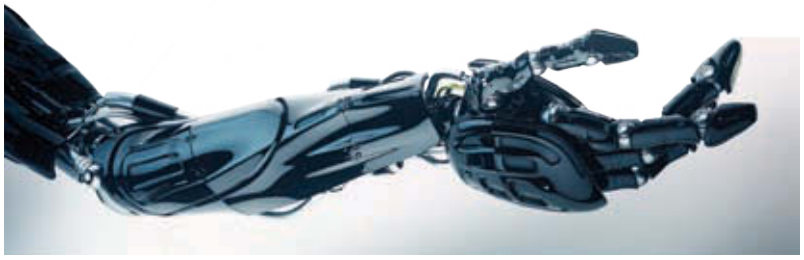

FIGURE 9.2 What advancements might help extend life expectancy?

Beyond following a balanced diet, getting plenty of sleep, including exercise into your lifestyle, avoiding being involved in an accident and eliminating stress, genetics plays a key role in deciding how long you live. The rest is up to science. Rather than using drugs or surgery to treat a patient, in the future, doctors might insert a gene or genes into a patient's cells.

Still in its infancy, **gene therapy** is an experimental technique that uses **genes** to treat or prevent disease. At present, this therapy is being used to treat conditions that do not have viable cures because it is risky and not considered safe. Researchers are testing several approaches to gene therapy, including:

- replacing a **mutated gene** with a copy of a healthy gene
- inactivating, or 'knocking out', a mutated gene that is not functioning properly
- introducing a new gene into the body to help fight a disease.

We also have the power to replace body parts with natural organs, mechanical organs or tissues derived from **stem cells**. An artificial heart or transplant of a real heart is able to add at least five years of extra life for people who need them. What about memory, athletic prowess and appetite?

A large range of technologies affect our ability to change not just life expectancy, but also everyday life.

gene therapy technique that uses the modification of genes to treat or prevent disease

gene segment of a DNA molecule with a coded set of instructions in its base sequence for a specific protein product; when expressed, may determine the characteristics of an organism

mutated gene the gene with an altered genetic sequence

stem cells special cells that are able to develop into many different cell types

elog-0806

INVESTIGATION 9.1

Life in 2050

Aim

To research potential future technologies and write a story about their implications

Method

1. Research and make notes on how current scientific research may affect life in 2050. Consider the following questions.
   - What future technologies and applications will change our lives?
   - How far might our life spans be extended?
   - Will we all become disease-free?
   - Will some people be more entitled to medical services than others?
   - How much of our bodies will remain organic and how much integration with computers and other synthetic materials can occur before we are no longer considered human?
2. Drawing on your research and notes from considering the questions, complete the following tasks:
   a. Creatively weave your findings into a science fiction story about life in 2050.
   b. Design a cover page for your story.
   c. Put together some promotional material for your story and include this on the back cover of your book.
   d. Share your story with your class.

Results

Create a science fiction story about life in 2050, including a cover page and promotional material for your story.

Discussion

1. Outline any improvements you would make to your story or covers.
2. Explain how different your story would be if it was about life on Earth in 2200.

Conclusion

Summarise your findings about possible future technologies and their implications.

on Resources

eWorkbooks	Topic 9 eWorkbook (ewbk-5059) Student learning matrix (ewbk-5063) Starter activity (ewbk-5061)
Practical investigation eLogbook	Topic 9 Practical investigation eLogbook (elog-0816)
learnon	Access and answer an online Pre-test and receive **immediate corrective feedback** and **fully worked solutions** for all questions.

9.2 Endless possibilities

LEARNING INTENTION

At the end of this subtopic you will be able to provide examples of how science fiction merges with science to predict new technologies and products, and outline the amazing scientific and technological advances that are emerging in the areas of medicine, engineering and agriculture.

9.2.1 Creative science

Faster? Stronger? More powerful? First introduced in the 1960s, the concept of bionic bodies and parts continues to captivate the human imagination. From the bumbling Inspector Gadget to the strong and resourceful Iron Man and the lighter and brighter Ant-Man (who was able to survive the journey into the Quantum Realm), the idea of using technology to build a 'better and stronger human being' has resulted in continuous technological advances — and not only for fictional characters.

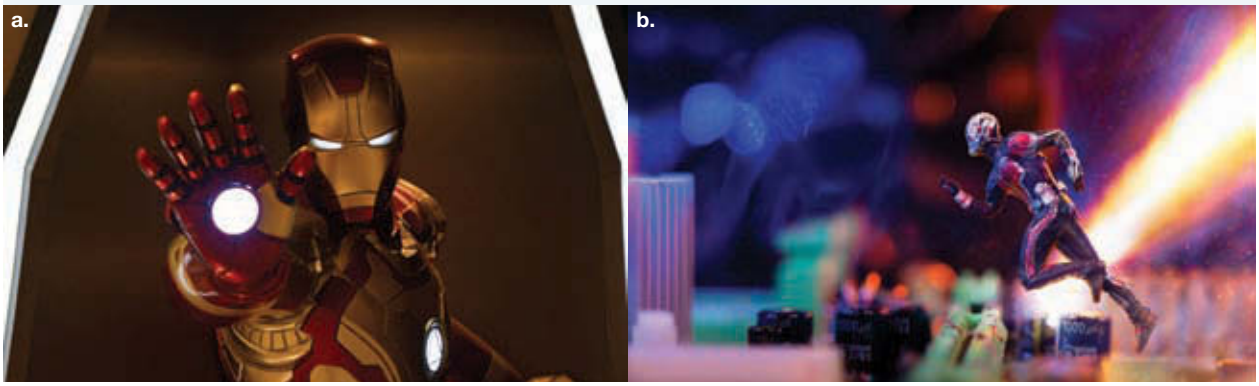

FIGURE 9.3 **a.** Iron Man and **b.** Ant-Man use technological advances to enhance their abilities.

A clever scientist realises that science is not just about thinking critically and with clarity, accuracy and detail. It is also about thinking flexibly and creatively, with an open mind. Reading, writing or watching science fiction can help unlock your mind's doors to take a step outside reality. Science fiction can take you to another universe where anything is possible, providing you with the opportunity to imagine endless creations.

CASE STUDY: Science fiction in books coming to life

Throughout history, many authors have penned literary works that explore the 'what if?' of the future, and how humans might use science to manipulate forces of natures. Authors such as Aldous Huxley (1894–1963) and Arthur C. Clarke (1917–2008) have had a considerable effect on scientific thinking by taking others on a journey beyond their wildest dreams.

Isaac Asimov was one such author, and is acknowledged as the father of robotics. His story *Evidence* (written in 1946) suggests that a well-programmed robot could not only look human but, if programmed with the Three Laws of Robotics, also be more ethical than many politicians. In *Evidence* Asimov writes:

> By using human ova and hormone control, one can grow human flesh and skin over a skeleton of porous silicone plastics … The eyes, the hair, the skin, would be really human, not humanoid … if you put a positronic brain and such other gadgets … inside, you have a humanoid robot.

In *The Bicentennial Man,* another title written by Asimov, the exploration of ethical issues in relation to robotics is explored, touching on the responsibilities humans have for their creations.

Numerous other stories, such as *The Minority Report* (1956) by Philip K. Dick, *War with the Robots* (1962) by Harry Harrison, *Jurassic Park* (1990) by Michael Crichton and even *Frankenstein* (1818) by Mary Shelley, explore the consequences and the rewards of using technology to alter our reality and the world we know.

9.2.2 Science and superheroes: can we create real superpowers?

Some people are fascinated by robots. For a variety of reasons, however, some people also fear them. Will the inclusion of friendly robots such as R2-D2 and WALL-E (shown in figure 9.4) within our culture bring about a greater acceptance of robots in the future?

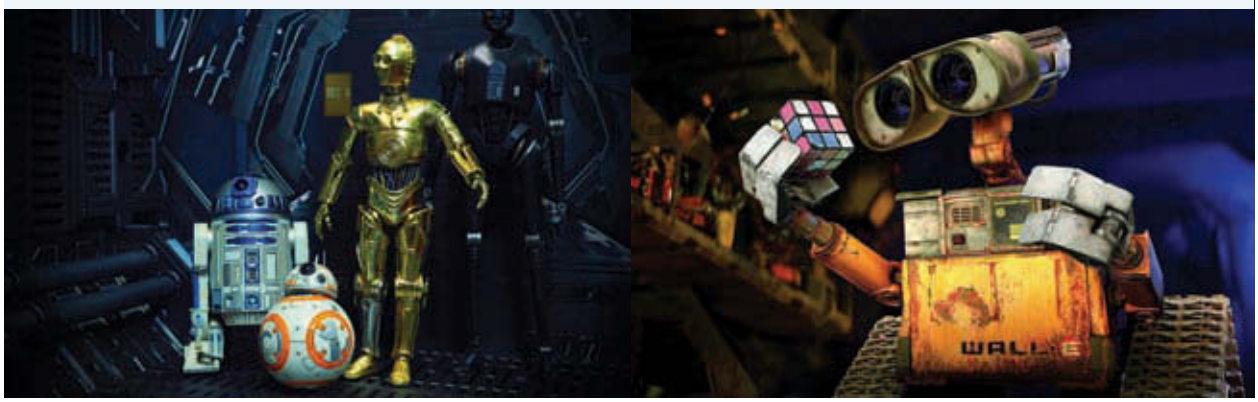

FIGURE 9.4 Do images of robots in the movies influence how comfortable we feel about the idea of them in the real world?

Can machines think?

Less than a decade after breaking the Nazi encryption machine *Enigma* and helping the Allied Forces win World War II, mathematician Alan Turing changed history a second time with a simple question: 'Can machines think?'

A growing area of computer science is **artificial intelligence** (AI). This booming industry is concentrated on building robots and smart machines capable of performing tasks that typically require human intelligence. Machine learning (ML) is the study of computer algorithms that improve automatically through experience. Normally, humans get better at tasks through practice and experience.

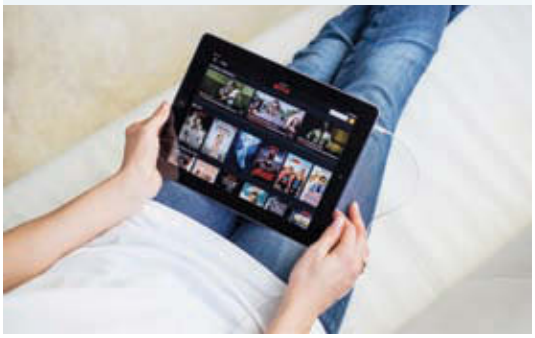

FIGURE 9.5 Based on what you watch, an algorithm on Netflix leads to the recommendation of targetted movies and shows, seen as 'Top Picks for You'.

Similarly, machines use statistics and computer science to enable a computer to learn how to do a particular task without being programmed to do so. These computers use experience to learn tasks. Getting a computer to tell the difference between a cup and a plate, for example, might involve this process:

- The machine is fed countless images of both. As a computer programmed to learn, it will then seek out patterns in the objects it 'sees'. In this sense, the experiences the computer has with the cups and plates allow it to distinguish between the two and eventually recognise them in future encounters.
- On its own, the machine analyses the features of both objects and learns that cups are taller and plates are wider, representing these differences with numerical values and organising them in space.
- The machine analyses this data on its own and develops its own algorithm to automatically fit the object so it can recognise it.
- While mistakes occur in the learning process, with repeated exposure the computer receives more data, allowing it to identify minute differences between the two objects. This enables it to build greater accuracy in recognising them.

This technology is already in use on our devices every time we apply a filter to sort our emails or convert speech into text on our mobile phones. It is also used whenever viewing recommendations pop up on our screens when shopping online or when logging into streaming services such as Netflix (shown in figure 9.5).

artificial intelligence
technologies that are able to perform tasks that usually require human intelligence

DISCUSSION

What are the rules for the modern robot? Security, safety and gender are considered the big concerns. As robots will be entering homes and workplaces, strict guidelines are hugely important. Discuss this with your team and construct a robot rule book.

on Resources

Weblink Is AI humankind's last invention?

9.2.3 New worlds

Genetically modified crops

Genetically modified (GM) crops are plants that have had their DNA modified using genetic engineering methods. They are a type of **genetically modified organism** (GMO).

genetically modified organism any organism that has had their genome altered in some way

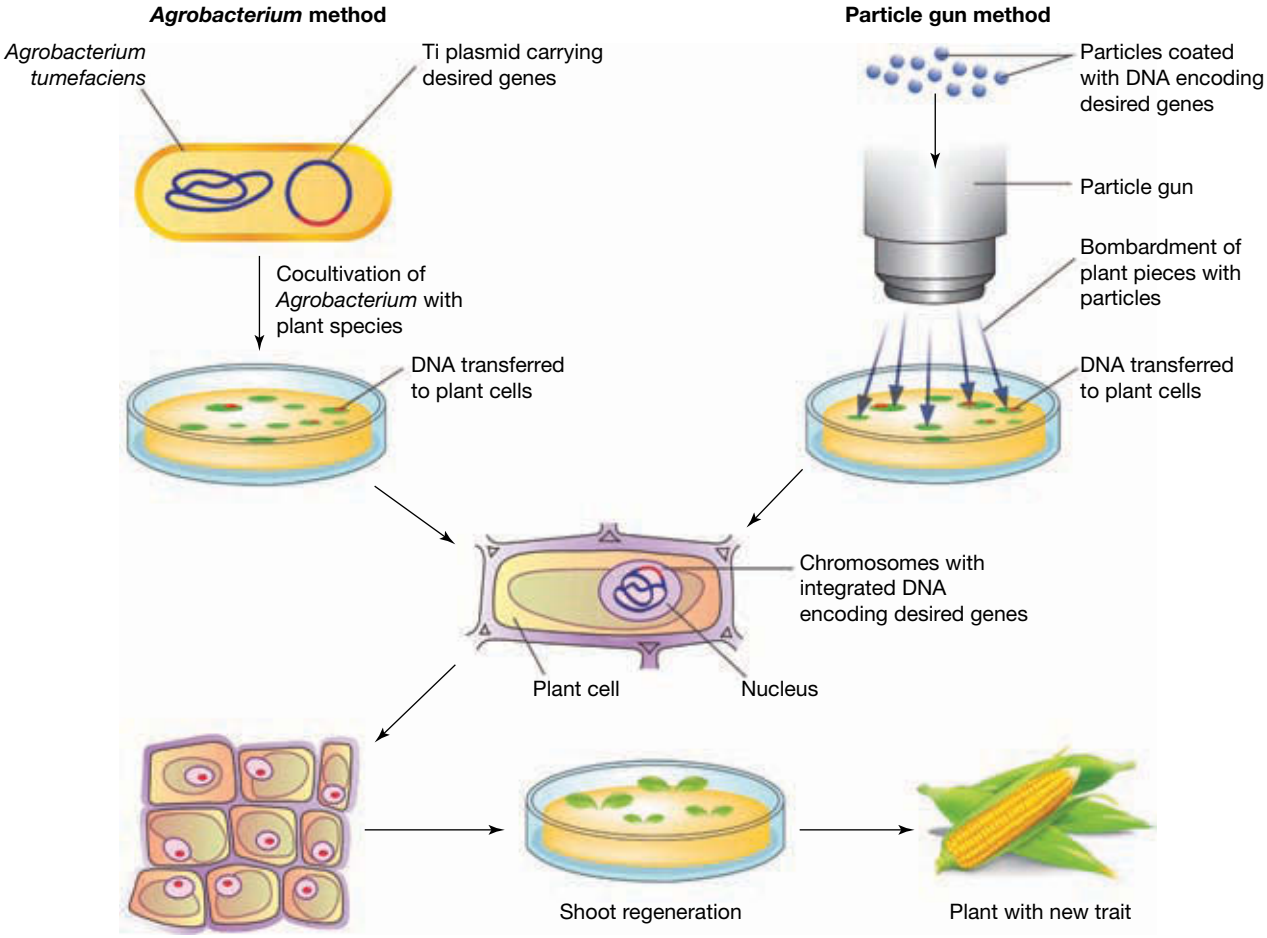

FIGURE 9.6 Making genetically modified plants

In the majority of cases, scientists aim to introduce a new trait into the plant that does not naturally occur in the species. Many foods are now genetically modified, such as canola, soybean, and corn. The majority of GMO foods on the market are either tolerant to herbicides and viruses or are insect repellent. These features are favourable because they may reduce the amount of potentially harmful chemicals used during the crop's growth and can result in higher yields.

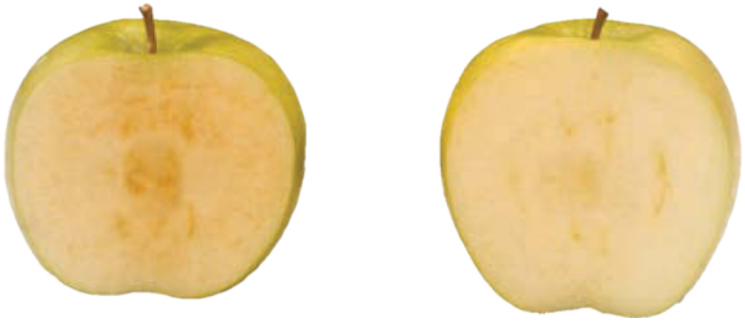

FIGURE 9.7 The Arctic apple (which recently arrived on American shelves) is juicier than a conventional apple and resists browning when cut, protecting its flavour and nutritional value.

Conventional apple Arctic® nonbrowning apple

DISCUSSION

Would you eat genetically modified food? Research published arguments for and against this issue. After reading the different views, decide on your viewpoint and present your arguments in a class debate on the issue.

Transplants and genetic engineering

In Australia in 2019, around 1500 organ transplant procedures occurred. Most of these were kidney transplants. In the United States, over 35 000 organ transplants were performed. While this seems like a huge number, over 100 000 are waiting for donations in the United States alone, with 20 people dying per day while waiting for an organ to become available.

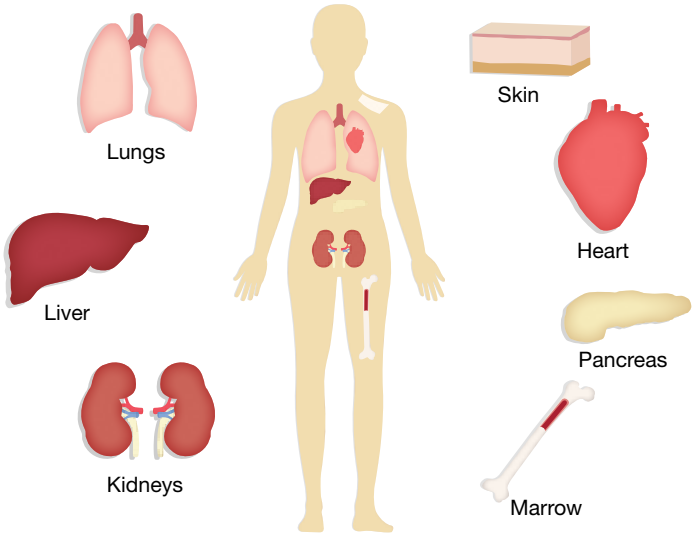

FIGURE 9.8 Some of the most common organs in transplant

The majority of transplants occurring around the world are for kidneys, lungs, the liver, the heart and the pancreas. These organs are in high demand and shortages exist around the world. Biotech companies such as eGenesis, which is located at Massachusetts Institute of Technology (MIT) and has the motto 'Engineering Hope', are quickly becoming important. In these facilities, scientists are researching gene editing technology to develop safe and effective human transplantable organs, tissues and cells. A **xenotransplant** involves the transplant of these organs between species.

Tissues that make up organs may also be derived from stem cells. An organ from a living donor lasts an average of 12 to 20 years, whereas a kidney from a deceased donor lasts around 8 to 12 years. Stem cells allow for a greater longevity to be achieved. In general, about 75 per cent of people who undergo a liver transplant live for at least five years.

xenotransplant a process in which organs for transplantation are taken from animals other than humans

A common organ transplant is for heart valves. Currently, two options are available for replacing this: a mechanical valve (as shown in figure 9.9) or one made of biological tissue. Both have their pros and cons. Mechanical valves last a lifetime but they come with an increased risk of blood clots, requiring their patients to take blood thinners to combat this. On the other hand, biological valves made from human, pig or cow tissue need to be replaced every 10 to 15 years, requiring patients to undergo further transplants in the future.

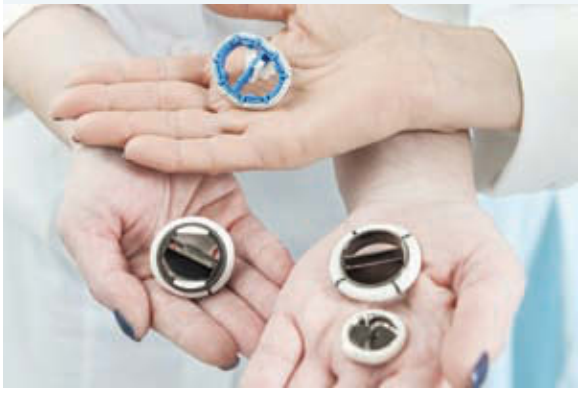

FIGURE 9.9 Artificial heart values

At eGenesis and other biotech companies, research is being conducted into moving beyond this to successfully transplanting kidneys, hearts and livers from pigs into humans. Pigs have been touted as the most appropriate donor because their organs are of similar size to ours. The main challengs are organ rejection by the recipient and the increased risk of animal-to-human disease transmission.

Genetically engineered pigs may one day be used to grow human-compatible organs that can be harvested and transplanted into the people who need them. In 2019, eGenesis successfully completed a $100 million financing deal led by Fresenius Medical Care Ventures (FMCV). The financing will be used to accelerate the company's xenotransplant research to help curb the organ shortage around the world.

Revivicor, a biotech company started by the same company that brought Dolly the cloned sheep to the world, is also working in this area. The company is breeding pigs that have some genetic similarities to humans. Obviously, many ethical considerations need to be taken into account with this process. The scientists call them GalSafe pigs, and they have added five human genes to the pigs' livers, kidneys and hearts. The hope is that the organs can be harvested and used for transplants, without their human recipients' bodies rejecting them.

Other options are also being studied. Researchers in South Korea are hoping to successfully transplant pig corneas into the eyes of humans by 2021. A group of scientists in the United States is also working on 'blankets' of pig skin that can be used to temporarily protect the skin of burn victims as they wait for skin grafts.

on Resources

Weblinks Facts and statistics on transplants in Australia

Organ donation in the United States

xenotransfusion a process in which other animals are used for blood transfusions for humans

Blood transfusions

Xenotransfusion is another medical marvel. In this case, the process involves transfusing the blood of human-compatible animals such as pigs into humans. In 2001, Hemopure, an oxygen-carrying compound derived from the blood of cows, was approved by the UN for use in South Africa to treat acute anaemia and address blood loss during surgery. The World Health Organization estimates that one in five South African adults are infected with HIV, and maintains this treatment is useful in South Africa's rural areas where safe blood is in short supply. Hemopure is still used for this purpose today in South Africa, and continues to be explored for its theurapeutic use.

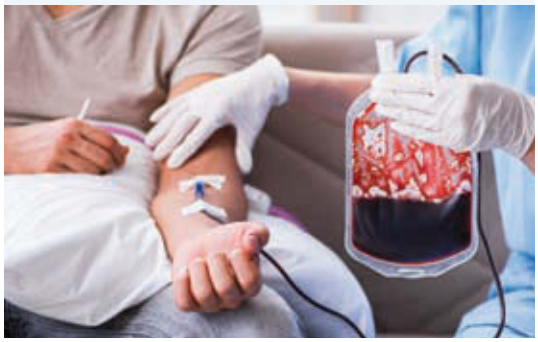

FIGURE 9.10 Hemopure can be used as an alternative to blood transfusion.

Platelet rich plasma therapy

Platelet rich plasma (PRP) therapy is all the rage in the **cosmetology** and plastic surgery industry, where facial rejuvenation and antiaging is often a focus. PRP therapy successfully treats balding in men and thinning hair in females, while also erasing fine lines and wrinkles and removing scars. First used in 1987 during cardiac surgery, it has also since been used to successfully treat certain musculoskeletal conditions, sporting injuries and arthritic joints. This includes treatment of injured tendons, ligaments, muscles and joints.

The therapy works through using the patient's own blood. Blood contains powerful growth factors and stem cells that, when injected into the injured site, stimulate and improve blood flow to the area. This provides the site with the nutrients it needs for cells to regenerate and repair the damaged tissue. The process is also used in chest and lung therapy and spinal fusion surgery with excellent outcomes. As shown in figure 9.11, a syringe is filled with platelet rich plasma which is then injected into the knee to help rebuild cartilage and manage pain due to conditions such as osteoarthritis.

The process is considered safe with minimal side effects because it uses the patient's own blood. Basically, a small amount of blood is removed from the patient, before the platelet rich plasma (liquid gold) is separated from the other components. It is then injected into injured sites, activating the body's natural healing response to promote accelerated healing (see figure 9.12).

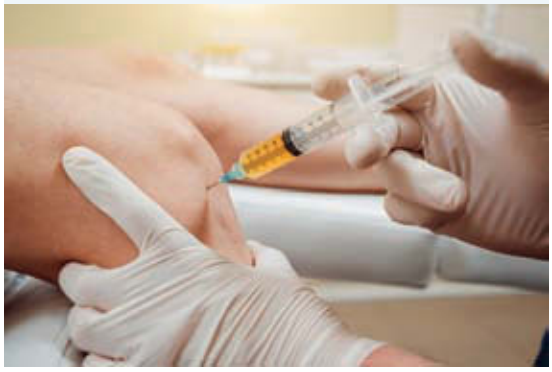

FIGURE 9.11 Injections of PRP can help rebuild cartilage.

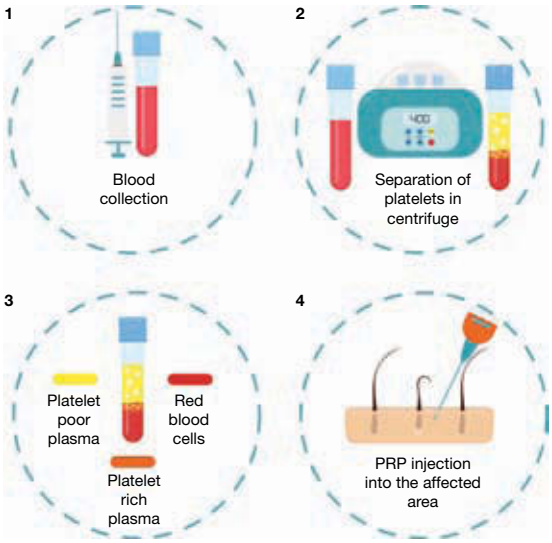

FIGURE 9.12 The PRP procedure

Enhancing athletic ability

What is the difference between winning a gold medal and a silver one, or between ranking first and ranking second? In many cases, enhancing the performance of an elite athlete by just 0.5 per cent is the difference between being a world champion or not. Athletes and their trainers have many tools at their disposal. One is **hypoxic** training, which involves sleeping and training intermittently in low oxygen levels, forcing the cardiorespiratory system to work harder than normal, a skill which is useful for athletes involved in endurance sports. During hypoxic training, athletes spend long days training and sleeping in special facilities. Some chose to train at a high-altitude training centre, while others do this in special oxygen tents at sea level. The end goal is to increase haemoglobin levels in the blood and improve the transport of oxygen around the body.

Another method to enhance athletic ability involves techniques that assist with shortening recovery times following a long, tough training session or match. This means the time it takes for the athlete to return to maximum strength is reduced. One such technique is **cryotherapy**. Famous athletes such as Cristiano Ronaldo and Rafael Nadal routinely undergo two- to three-minute whole-body cryotherapy sessions in a cryotherapy machine.

platelet rich plasma blood plasma which is rich in a patient's own platelets that can be used to treat injuries and in cosmetology

cosmetology the study and application of beauty treatment

hypoxic a condition in which oxygen levels are reduced

cryotherapy a form of cold therapy which exposes the body to extremely low temperatures for up to three minutes to promote healing at the cellular level

These special walk-in chambers emit liquid nitrogen into the air to reach temperatures as low as –160 °C. The purpose of this treatment is to treat inflammation and bruising and to accelerate muscle recovery. At cold temperatures, blood vessels constrict, through **vasoconstriction**, reducing the flow of blood to affected areas, and so reducing inflammation around soft tissue injuries before they get worse. The exposure to cold temperatures also helps athletes relax through the release of adrenaline, reduces sensations of pain and gives them a natural high.

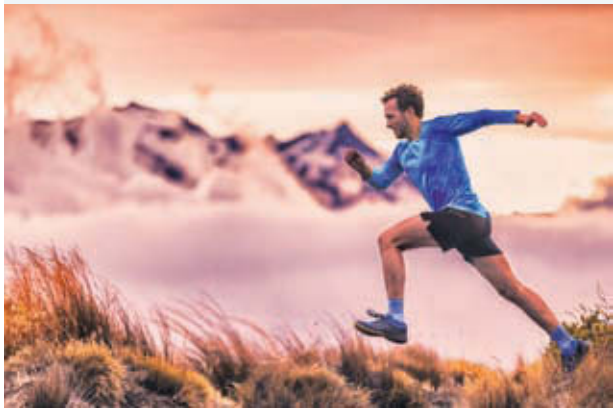

FIGURE 9.13 High-altitude training is often adopted by athletes to enhance athletic ability.

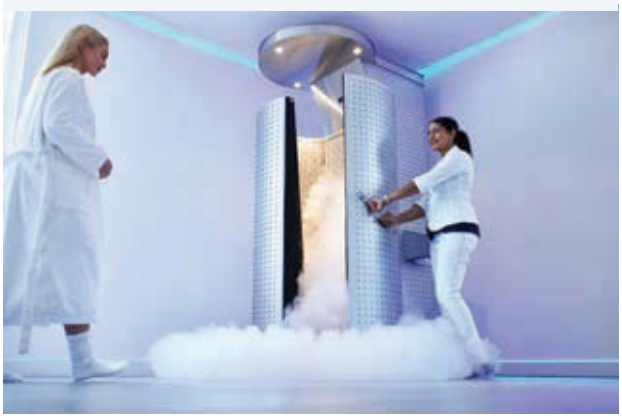

FIGURE 9.14 Cryotherapy machines emit liquid nitrogen.

ACTIVITY: Researching medical technologies and innovations

Research one of the technologies or innovations explored in section 9.2.3. Create a poster of this innovation, outlining your research and the pros and cons of the technology.

9.2.4 Cyberpunk

Films such as *Blade Runner*, *Alita: Battle Angel*, *Ready Player One* and the *Matrix* trilogy provide examples of cyberpunk. This form of science fiction is a blend of **cybernetics** and punk.

The term became widespread in the 1980s, especially to describe novels from authors such as William Gibson and Bruce Sterling. Cyberpunk often explores possible near-futures of Earth that resemble dystopia rather than utopia.

Many cyberpunk stories present a conflict between individuals, artificial intelligence and big corporations. The main characters in these stories are often alienated loners, living on the edge of their society. Their lives are usually ravaged by the negative effects of advanced technology, with even their own bodies often having undergone some form of invasive modification. In these possible futures, the advanced technology may be blended with a loss of social order, control and morality.

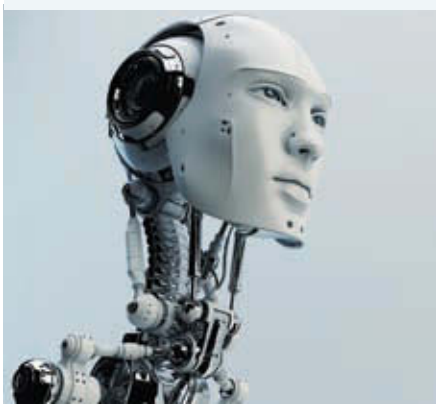

FIGURE 9.15 Robots and artificial intelligence are often involved in cyberpunk.

vasoconstriction narrowing or constriction of the blood vessels

cybernetics the science of communications and automatic control systems in both machines and living things

Over the last few years, offshoots of the cyberpunk genre have resulted in the birth of related genres such as biopunk, steampunk and postcyberpunk. A heartening aspect of postcyberpunk is characters who act to improve social conditions or at least try to prevent their further decay. Will your creative science fiction writing produce another science fiction genre? Will cyberpunk inspire future scientists to develop new and exciting technologies?

ACTIVITY: Writing a short cyberpunk story

Write a short story that leads on from the following: *I woke up at 2.30 in the afternoon in a hospital bed. Two things were different. My skin had been peeled off my left arm, exposing electronic circuitry, and my right foot was missing.*

9.2.5 The science of movies

Many early science fiction stories are being adapted into movies, while new science fiction stories continue to inspire and set synapses firing. Some science fiction movies explore DNA and genetic engineering (for example, *Gattaca*, *Jurassic Park* and *X-Men*). Other movies take us on journeys through time and space (for example, *Star Trek*, *The Matrix* and *The Time Machine*). The issues and chaos of disease are expressed in *Outbreak*, *Contagion* and *The Andromeda Strain*, and the potential dangers of robotics are woven into movies such as *I, Robot* and *2001: A Space Odyssey*.

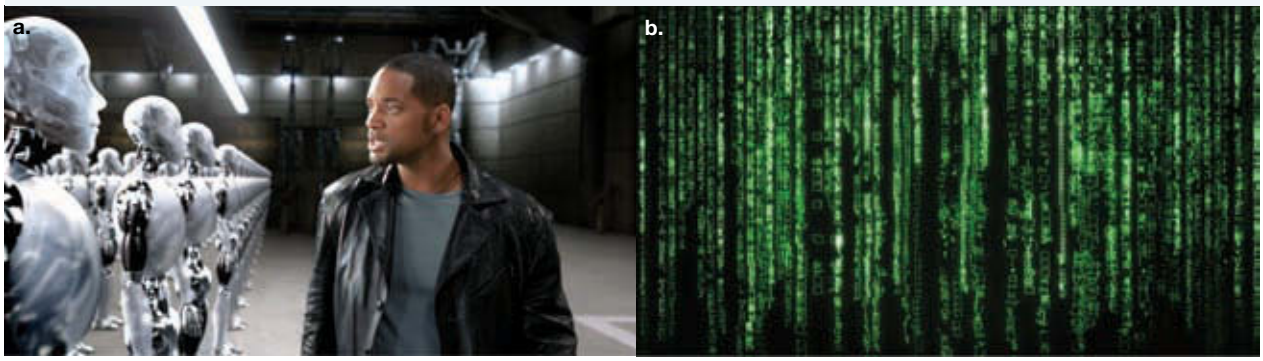

FIGURE 9.16 Science fiction movies help inspire future technologies **a.** I, Robot and **b.** The Matrix

Movies such as *Contagion* and *Outbreak* seemed to parallel real life during the COVID-19 **pandemic**, when a mutated strain of the SARS virus first appeared in Wuhan, China, in December 2019. Indeed, the *Contagion* scriptwriter, Scott Z. Burns, conducted months of in-depth research into the science of pandemics, hiring a team of epidemiologists to help develop a realistic plot and train the actors to take on the roles of health officials, doctors and scientists. Just like in real-life, health authorities in the movie needed to work together to determine how contagious the virus was, whether people without symptoms could infect others and who exactly was susceptible.

Examining COVID-19, the disease quickly spread throughout the world, resulting in many fatalities, a shortage of medical and food supplies (and even toilet paper), and the lockdown of many economies around the world. These changes threw the world into a deep recession, with high levels of unemployment, stock market crashes and the shutdown of entire industries.

By the end of August 2020, almost 25 million people worldwide were known to be infected, with more than 800 000 deaths. The United States of America, Brazil, Mexico, India, Spain, Italy, France and the United Kingdom had the greatest number of recorded fatalities as of this date. The parallels between this reality and the fiction of movies shows the depth of research conducted for the science involved, allowing for this deep connection between the two.

pandemic a widespread outbreak of a disease that affects multiple countries in different regions globally

ACTIVITY: Watching science fiction films

Watch a science fiction movie of your choice. Options include *Gattaca*, *X-Men*, *Star Trek*, *The Time Machine*, *Outbreak*, *I, Robot*, *Frankenstein* and *20 000 Leagues Under the Sea*.

a. Construct a mind map to summarise what the movie was about.
b. Construct a PMI chart in which the 'P' lists the accurate science in the movie and the 'M' lists the inaccurate, false or misleading science. Under 'I', list things that you found interesting or inspirational about the movie.
c. Share your PMI chart with others, adding any new ideas that you agree with to your chart.
d. Suggest changes that you would include if you were to remake the movie.

on Resources

eWorkbook Inventions and innovations (ewbk-5064)

Video eLesson Faster computing (eles-1077)

assesson Additional automatically marked question sets

9.2 Exercise

learnon

To answer questions online and to receive **immediate feedback** and **sample responses** for every question, go to your learnON title at www.jacplus.com.au.

Select your pathway

LEVEL 1	LEVEL 2	LEVEL 3
Questions	Questions	Questions
2, 3	1, 4, 6	5, 7, 8

Remember and understand

1. Will computers become more intelligent than human beings? State whether you agree or disagree and provide two implications this may have.
2. Explain what artificial intelligence is.
3. Suggest three fears that people may have about future robots, computers, chemicals or genetically engineered organisms.

Apply and analyse

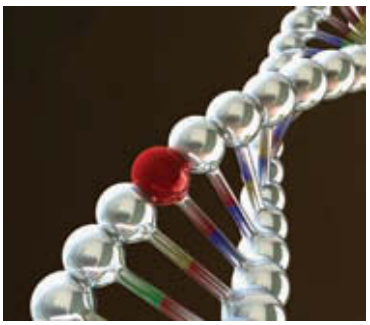

4. Two students observed the figure shown. One student suggested that the red sphere indicated a mutation in the DNA sequence of a gene; the other student, however, disagreed. Which student do you think is correct? Justify your response.
5. *Nature never appeals to intelligence until habit and instinct are useless. There is no intelligence where there is no change and no need of change*. Discuss what you think H. G. Wells meant by this in his novel *The Time Machine*.
6. Explain how important you think science fiction is in addressing issues that may affect humanity in the future. Describe how it may help us deal with the ethical dilemmas we may face with increasing progress in biotechnology, genetic modification and computing.

Evaluate and create

7. SIS Imagine that you have created a new gene. Its modified DNA sequence codes for a feature that humans do not currently possess. Use the internet and your own imagination to address the following.
   a. Describe the new feature that this gene codes for.
   b. Is the gene going to be inserted into any cell that is not a sex cell or into the sex cells? Explain why.
   c. Outline three reasons for the creation of this new gene.
   d. Describe how this gene is going to be inserted.
   e. Who will have access to this gene technology? Explain why.
   f. Write a science fiction story that includes your responses to parts (a)–(e).
8. Comment on the social implications of science fiction movies and novels. What are four of the most important social considerations? Provide examples of each of these.

Fully worked solutions and sample responses are available on your digital formats.

9.3 From superheroes to super science

LEARNING INTENTION

At the end of this subtopic you will be able to explain the role that superheroes have in helping researchers reach the limits of human potential using innovative approaches.

9.3.1 Super science

What science can be identified in the stories of superheroes? Where do the ideas of superpowers come from? Where do scientists get ideas and inspiration for new technologies and products?

How farfetched is the idea that radiation could mutate human DNA to give humans altered abilities? Does this serve any purpose for the future of science and technological advancement? Elon Musk dreams of creating a million-person city on Mars but first he needs to find humans who are resistant to radiation.

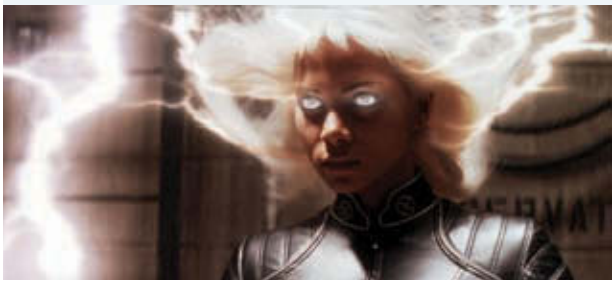

FIGURE 9.17 Are superpowers such as those of Storm in *X-Men* possible for humans to possess? How might science allow for these powers to be achieved?

on Resources

Weblink Elon Musk's plans to colonise Mars

9.3.2 Superman

Superman (the character shown in figure 9.18) was created in 1938 by Jerry Siegel and Joe Shuster. The story starts with Superman being sent as a baby from his home planet, Krypton, by his parents because his planet is about to explode. It makes sense that he was sent to Earth because the lower gravity and high energy from our sun gives him an increased chance of surviving. The gravity difference between Earth and Krypton contributes to some of his superpowers. Superman's energy is thought to come from the Sun. The creators may have taken

this idea from the way in which plants use light energy in their process of photosynthesis. If this were the case, did Superman's cells use the light energy to trigger some kind of nuclear reaction (like cold fusion), or did he have some way of storing the massive amount of energy that he would have required for all of his super-activities? When Superman is exposed to kryptonite, some of his symptoms are similar to radiation sickness; does that mean that kryptonite is radioactive? Where would kryptonite fit into our periodic table? Would it fit among the very heavy elements?

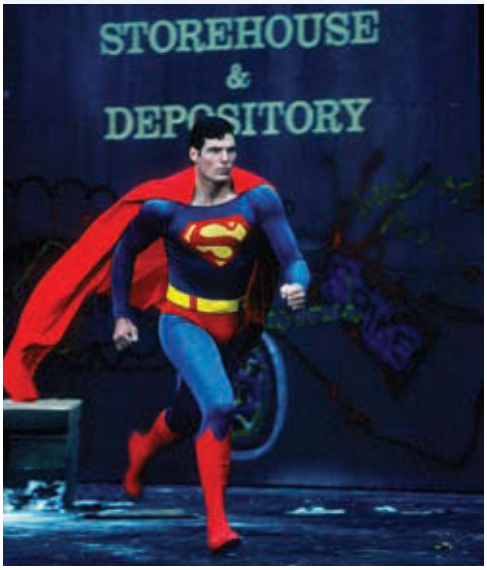

FIGURE 9.18 Many aspects of Superman's story can be considered using science.

9.3.3 The Incredible Hulk

In *The Incredible Hulk*, Dr Bruce Banner, a nuclear scientist, is accidently exposed to gamma rays and becames a giant with tremendous strength and green skin. The explanations behind how his transformation occurs vary. In a recent movie version, his father had modified DNA in his germline cells, which he then passed to Bruce. When Bruce's experiments in nanotechnology led to his exposure to a massive dose of gamma radiation, the radiation acted as a catalyst to express the modified DNA. The incredibly fast and immense cell replication required for Bruce to become the Incredible Hulk (as shown in figure 9.19) and then somehow lose the extra mass to become the meek Bruce again is difficult to explain.

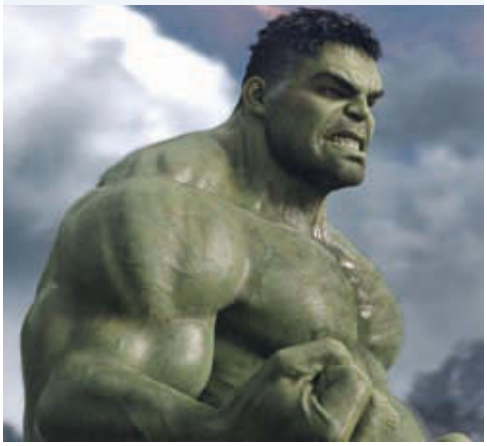

FIGURE 9.19 The Incredible Hulk was created as a result of gamma radiation. How might gamma radiation affect cells normally?

The character of the Incredible Hulk was created by Stan Lee and Jack Kirby in 1962. Science has changed a lot since the 1960s and that has affected how Bruce Banner's transformation is explained. What type of superheroes could be created using pioneering science that is happening now?

9.3.4 X-Men

The theory of evolution on Earth suggests that it took billions of years for life to evolve from single-celled organisms to the life that we see today. For the X-Men, however, it took only a couple of generations for significant mutations in hundreds of individuals to give them unique powers and abilities. This idea of a burst of mutations that radically changed some of our species into X-Men matches that of punctuated evolution suggested by Niles Eldridge and Stephen Jay Gould, rather than Darwin's evolution by a slow process of gradual change.

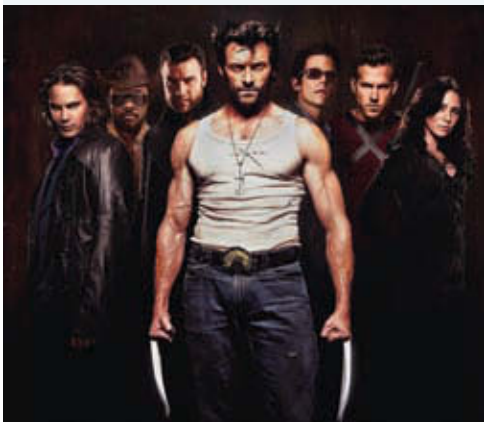

FIGURE 9.20 Can mutations lead to superpowers as rapidly as they do in the *X-Men* francise?

The X-Men go by the name *Homo sapiens superior* rather than *Homo sapiens*, suggesting that they are a human subspecies. If so, they would be able to interbreed with humans and produce fertile offspring.

Different types of radiation are involved in the explanation for how the Incredible Hulk and Spider-Man gained their superpowers. Could radiation have been involved in the radical mutations that created the X-Men?

9.3.5 Spider-Man

In the Spider-Man story, after being accidentally bitten by a radioactive spider, Peter Parker gains special powers. He has incredible speed, amazing strength, a knack for climbing walls, and (in some versions of the story) can fire sticky, silky thread from his wrists. Although at first it seems far-fetched that the venom of this spider had such an effect, think about it a little more. Did the radiation alter the spider's DNA so that the venom produced was able to trigger mutations within the DNA in Peter's cells? If these mutations were then expressed, could they lead to spider proteins being synthesised, resulting in particular characteristics that Peter did not have before?

How does Spider-Man climb up walls? Spiders are covered in tiny hair-like structures called setae (shown in figure 9.22). Molecular interactions between these and surfaces such as walls and ceilings enable spiders to climb easily. The claws on a spider's feet are used to grip rough surfaces, while the setae are used to grip smooth surfaces. Peter's webbing is an adhesive polymer that mimics spider silk, which has a tensile strength almost equal to steel.

The melding of Spider-Man's superpowers can inspire scientists to use their imaginations and apply new thinking to fields such as bionics or **biomimicry**, using inspirations in nature to develop new products and technologies. Already a team of Italian scientists is suggesting that their latest nanotechnology discovery may unlock the secret to a wall-scaling Spider-Man suit.

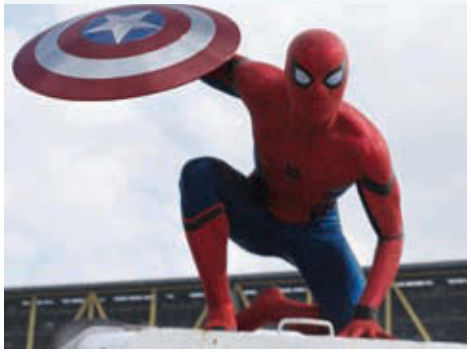

FIGURE 9.21 Spider-Man seems to have many superpowers that are similar to the everyday abilities of spiders.

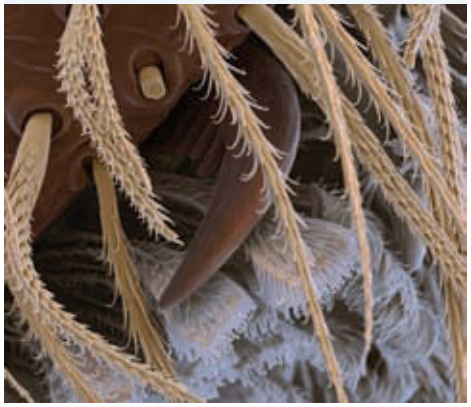

FIGURE 9.22 Coloured scanning electron micrograph (SEM) of a claw and hairs (setae) on a spider's foot pad

9.3.6 Biomimicry

Biomimicry is the practice of developing new products and technologies that are based on replicating or imitating designs in nature. Millions of years of evolution has often solved problems in ways we can harness to create useful technologies. The most famous example of biomimicry is the invention of Velcro in 1941 by George de Mestral, a Swiss engineer. He was inspired by burrs that stuck to his dog's hair.

biomimicry the practice of developing new products and technologies based on replicating or imitating design in nature

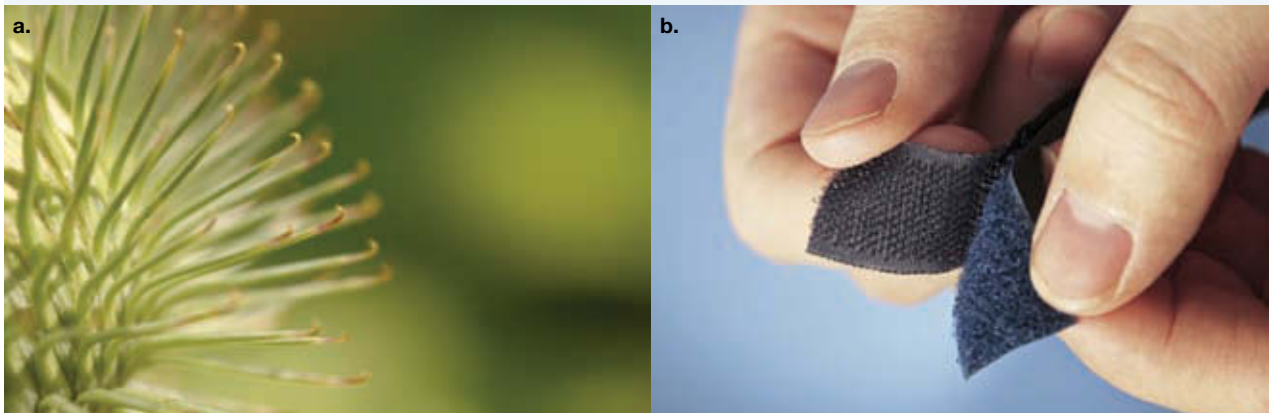

FIGURE 9.23 **a.** A close-up of a burr. The casing of the seed allows it to hitch a ride on animals and disperse. **b.** Velcro mimics the action of burrs.

Another example of biomimicry is superhydrophobicity or the **lotus effect**. The surfaces of lotus leaves are bumpy, causing water to bead and roll off. Scientists have developed a way to chemically treat the surface of plastics and metals in a similar way, allowing water to roll off.

Scientists have marvelled at the intricate patterns of **silica** within the cell walls of tiny single-celled algae called **diatoms**. They have also been impressed with the ability of diatoms to manipulate silicon at nanoscale levels (around one billionth of a metre), and they have genetically engineered some diatoms to manufacture working valves of specific shapes and sizes. These valves are then used in silicon-based nanodevices that can deliver drugs to target cells within human bodies. This is an example of **biosilification**.

lotus effect the repellence of water on the surface of lotus leaves; also known as superhydrophobicity

silica a hard colourless mineral; also known as silicon dioxide

diatoms tiny, single-celled algae

biosilification the ability to manipulate silicon at the nanoscale that involves the use of living cells

Van der Waals forces very weak molecular interactions

on Resources

Video eLessons
- Diatoms (eles-2744)
- The lotus effect (eles-2743)
- Velcro (eles-2742)

9.3.7 Science mimics life

Dr Sangbae Kim is an expert in rapid prototyping methods for biologically inspired robotic systems. He uses ideas of mechanisms used by animals, such as how they move, to create mobile robots. One of his robots is the Stickybot (shown in figure 9.25), which has foot pads inspired by the feet of the gecko that allow it to climb walls at a speed of about 1 m/s.

The tiny hairs (setae and spatulae) on the pads of a gecko's feet cling to surfaces using a molecular interaction known as **Van der Waals forces** (see figure 9.24).

Van der Waals forces are a form of intermolecular attraction that occurs between atoms or molecules. This sort of interaction tends to be very weak because it is a short-range electrostatic attractive force between uncharged molecules, arising from the interaction of permanent or transient electric dipole moments (attraction between the positive and negative ends between molecules such as water).

This helps to support the gecko's weight as it scurries up walls (in the same way that similar structures work for spiders). Kim has covered Stickybot's feet with hairs made of silicone rubber. Later models of this design could be used for repairing underground oil pipelines or cleaning windows in multistorey buildings.

Another of Kim's robots is his cockroach-inspired hexapod, iSprawl, which can run up to 15 body lengths per second over rough terrain (see figure 9.26).

FIGURE 9.24 **a.** Van der Waals forces and **b.** the setae and spatulae of gecko's feet

a.

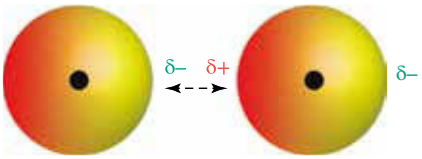

b.

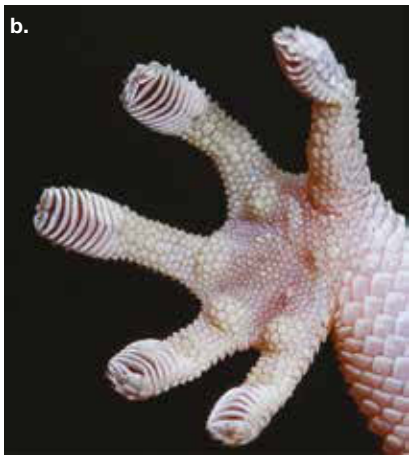

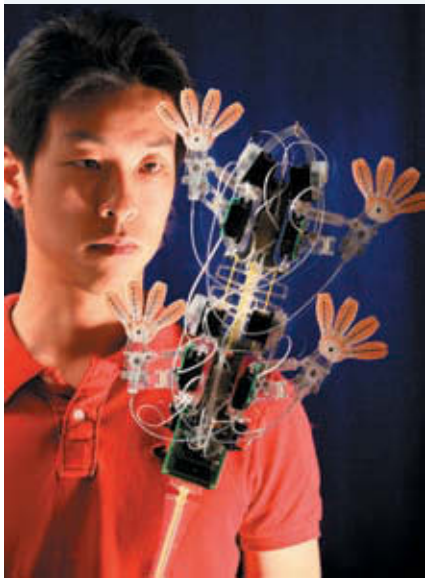

FIGURE 9.25 Dr Sangbae Kim

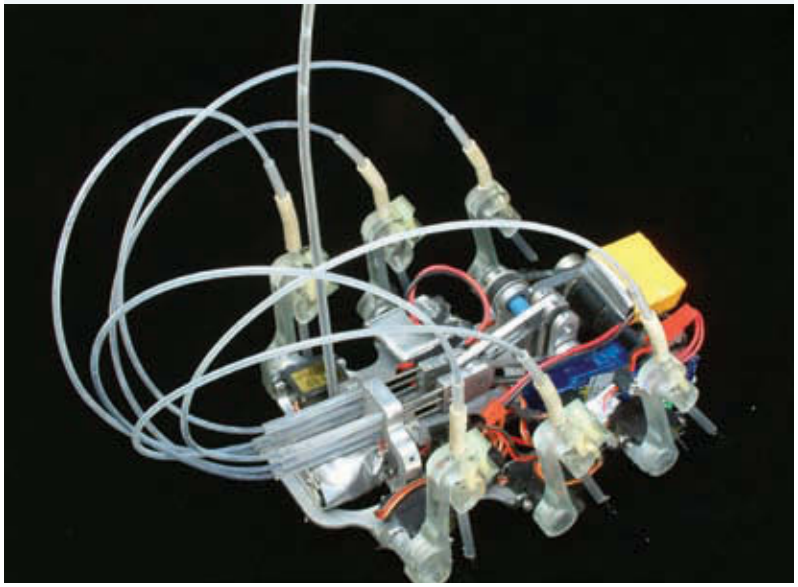

FIGURE 9.26 A model of the iSprawl

ACTIVITY: Robots and biomimicry

Use the internet to find examples of robots that have been inspired by animals. Compare your findings to others in your class. Sketch your own robot design using biomimicry.

elog-0619

INVESTIGATION 9.2

Using biomimicry to design a car

Aim

To use biomimicry to design a futuristic flying car

Materials

- pen
- paper
- various items to make a model of your design (for example, plasticine and cardboard)

Method

1. In this task you will design a futurist flying car by taking hints and ideas from various organisms that exist in nature.
2. Research different aspects from the natural environment (living or non-living) and brainstorm a list of ideas that you think would be useful for the design of the car.
3. Be sure to keep track of which features of each organism or phenomenon you are using to put together your design.
4. If time allows, you may make a model of your car. You may not be able to use the materials you wish to use, but you can make a scale model using materials such as plasticine and cardboard.
5. Once you have finished designing your new car, share the design with the class, outlining all the exciting new features you have included and how these will improve the functionality of your car.

Results

Draw a clear diagram of your car. Label each feature of the car and what element from nature inspired its design.

Discussion

1. Justify the inclusion of each feature in your futuristic car.
2. Explain how each of the features was inspired by nature.

3. Looking at other designs, could you make any improvements to your car design? If so, describe these in detail.
4. What are two features in current cars that may have been inspired by nature?
5. How might you test the efficiency of a car if you were able to make it in reality?

Conclusion

Summarise your findings and outline how biomimicry was used to design a futuristic flying car.

9.3.8 Emergent technologies coming from science fiction

How has science changed from the 1960s, 1970s and 1980s to today?

Just as movies reflect the anxieties, beliefs and values of the cultures that produce them, they also help to shape and solidify a culture's beliefs. Embedded in these complex story lines are often hints about the future of science and technologies that are being developed.

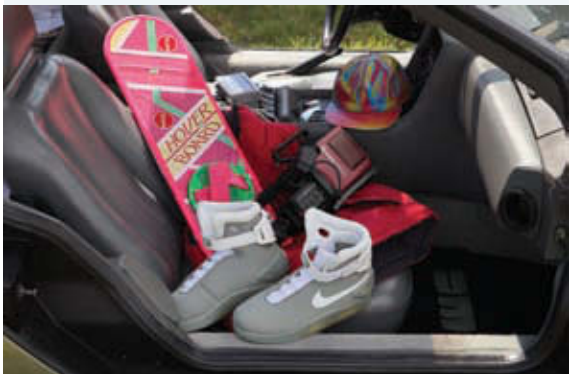

FIGURE 9.27 Props from *Back to the Future II*, including the hoverboard and a pair of self-tying shoes. Are any of these a reality?

Often times, product placement of future technologies give people an idea of what is to come. The *Back to the Future* movies (1985, 1989 and 1990) featured flying cars, ideas of time travel and Marty answering the phone with his glasses. Google Glass, developed in 2012, gives users the ability to do the same thing while also letting them interact with the internet through voice commands. Marty is also shown using a tablet given to him by Doc, which was still a prototype in 2000 and was not part of most people's awareness in the 1980s. In these movies, we can also see fingerprint scanning technology being used to pay for things like taxis and for unlocking doors.

Images of Marty McFly riding a hoverboard (shown in figure 9.27) in 1989's *Back to The Future II* were circulating in people's minds well before self-balancing scooters became a reality in 2013.

The film *Total Recall* (1990) gave the world driverless cars. Autonomous vehicles have also been depicted in television shows, where sensors and software are combined to control, navigate and drive the vehicle. Self-driving cars are currently being tested by Tesla and Google.

In 2020, Zoox also highlighted its work in this area, publishing a video showcasing one of its retrofitted Toyota Highlander driverless cars driving in downtown San Francisco for one hour, performing a range of complex manoeuvres in heavy, multi-lane traffic on densely populated streets. These cars come with built-in perception systems and decision-making technology, used to identify, predict and appropriately respond to objects it encounters, such as construction sites and workers, pedestrians, other cars and traffic lights, similarly to how a 'real' driver would respond.

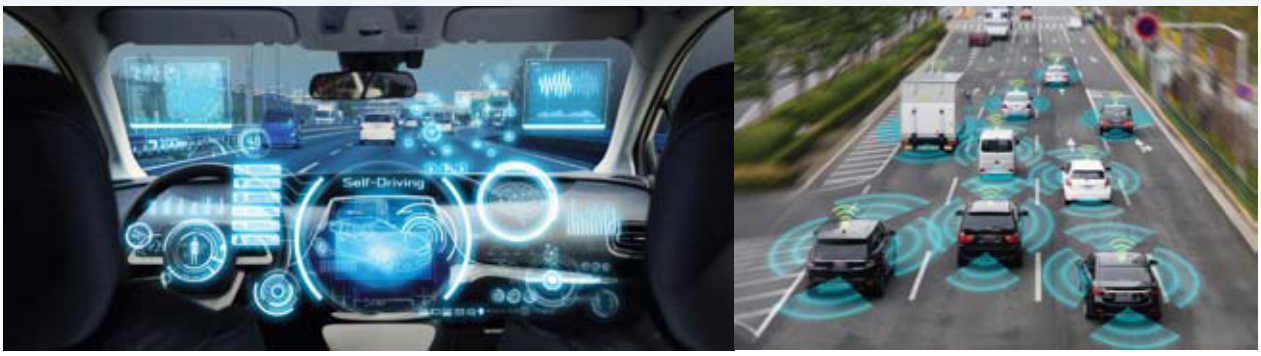

FIGURE 9.28 Some schematics of how driverless cars would work

on Resources

eWorkbook	Science under scrutiny (ewbk-5066)
assesson	Additional automatically marked question sets

9.3 Exercise

learnon

To answer questions online and to receive **immediate feedback** and **sample responses** for every question, go to your learnON title at www.jacplus.com.au.

Select your pathway

LEVEL 1	LEVEL 2	LEVEL 3
Questions	Questions	Questions
1, 2, 3, 5, 10	4, 6, 7, 11, 13	8, 9, 12, 14, 15

Remember and understand

1. Suggest why going to a planet with a lower gravity might give Superman an increased chance of survival.
2. Describe the term *biomimicry*.
3. Outline three products or technologies that are based on mimicking nature.
4. Describe the symptoms of radiation sickness and ways to treat it.
5. What are gamma rays and why are they dangerous to living things?
6. Describe Van der Waals forces and explain how they help geckos to climb walls.

Apply and analyse

7. a. Explain if X-Men are a different species to non-mutant humans.
   b. Discuss the implications of this.
8. a. Explain why the Incredible Hulk would have to have incredibly fast cell replication.
   b. Suggest where these cells go when he shrinks back to being Bruce.
9. Research cold fusion. Describe two applications or experiments related to this.
10. If Bruce Banner's father's modified DNA was in cells that were not sex cells, would it still have been passed on to Bruce? Explain.

Evaluate and create

11. Is it possible for foreign DNA to make its way into the human genome? Justify your response.
12. If spider DNA was inserted into Peter Parker's DNA, suggest how that could result in Peter expressing spider characteristics. Draw a clearly labelled diagram to support your response.
13. SIS Find out more about Superman's kryptonite. Based on the information you have found, suggest where it would fit into the periodic table and create a fact sheet or poster outlining its properties.
14. SIS Research and describe theories about gradualism versus punctuated evolution. Which do you think is the best theory? Justify your response.
15. SIS Think of two ways you could apply biomimicry to solve real world problems. Construct a PMI (Plus Minus Interesting) that evaluates your suggested applications.

Fully worked solutions and sample responses are available on your digital formats.

9.4 The nanoworld

LEARNING INTENTION

At the end of this subtopic you will be able to describe the nanoscale and how this affects the creation of nanotechnology through the development of nanotubes, nanowires and nanobots.

9.4.1 Tiny, but packing a powerful punch

When we immerse ourselves into the world of nanotechnology, we need to learn to think very, very small. So small that many of nature's laws that work in the big world no longer work in the same way! When we talk about **nanotechnology**, we need to think in **nanometer** (one billionth of a metre, or 0.000 000 001 m).

Although our thinking about nanotechnology needs to be small, the implications and potential applications of nanotechnology are enormous. In fact, they are so fantastically enormous, imagining and predicting the potential of what they can be is very difficult.

Nanotechnology has already enabled us to develop super-smart and super-strong materials and medicines, but what new technologies are yet to emerge from this technology? Will you be one of the scientists who contributes to the creation, development and application of technologies that are currently beyond our wildest dreams?

9.4.2 Nanotubes come on strong

Nanotubes are a unique class of materials because their properties depend on not only their composition but also their geometry. Factors such as their diameter, the number of walls they have, their length, the forces of attraction they experience with neighbouring atoms (also known as van der Waals forces, covered in section 9.3.7), and their quality all affect their properties and performance, adding to their uniqueness. Since nanotubes are influenced by their geometry, working with them is proving to be a major challenge. As the name suggests, nanotubes are tiny strands of atoms that easily bind together to form bundles called nanotube superfibres.

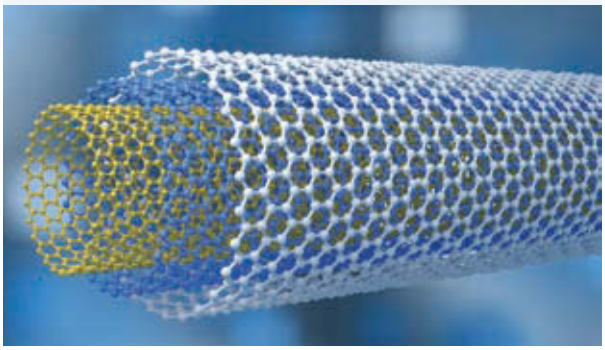

FIGURE 9.29 Nanotube superfibres

Since they are used in engineering, making larger nanotubes to make bulkier materials is one of the puzzles that scientists around the world are trying to crack. Researchers around the world are looking at ways to work with nanotube superfibres in different applications that will transform the future of engineering and technology. For example, nanotube composites are currently used in the medical and biotechnology industries for drug delivery, wound healing, stem cell therapy, tissue engineering and biosensors (see figure 9.30).

Many types of nanotubes are possible, but the ones most scientists are currently interested in are carbon nanotubes. Normally, pure carbon exists in different forms known as allotropes. Common allotropes of carbon include diamond, charcoal and graphite or graphene. All these substances are made solely of carbon atoms

nanotechnology a rapidly developing field that includes studying and investigating our environment at a molecular level (on the nanoscale) and then applying what we learn to a variety of technologies

nanometer one billionth of a metre

nanotubes cylindrical molecules usually made of a single layer of carbon atoms

but they differ from each other in the way the carbon atoms are arranged, and this effects the characteristics of the substance.

Carbon nanotubes are a more recent innovation in science and technology and get their name because they are tubes made of carbon with diameters typically measured in nanometers (remember that 1 nm = 10^{-9} m). Carbon nanotubes (also known as CNTs) are made up of single layers of carbon atoms, known as graphene, which are rolled and made into cylinders. Long, stretchy carbon nanotubes have the potential to make the concept of space elevators a reality. To make one, NASA would need nearly 231 746 kilometres of nanotubes.

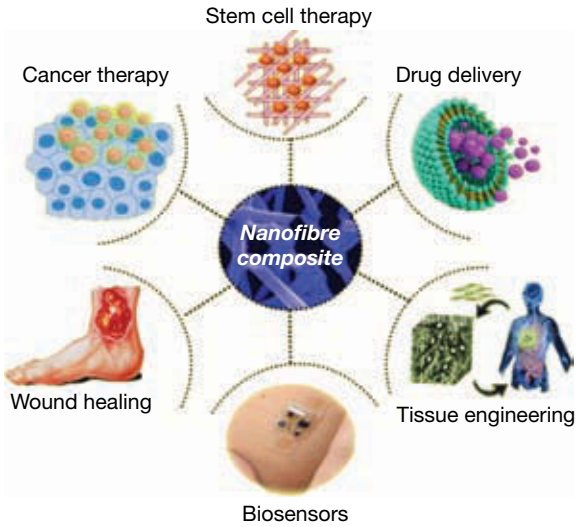

FIGURE 9.30 The uses of nanofibre and nanotube composites

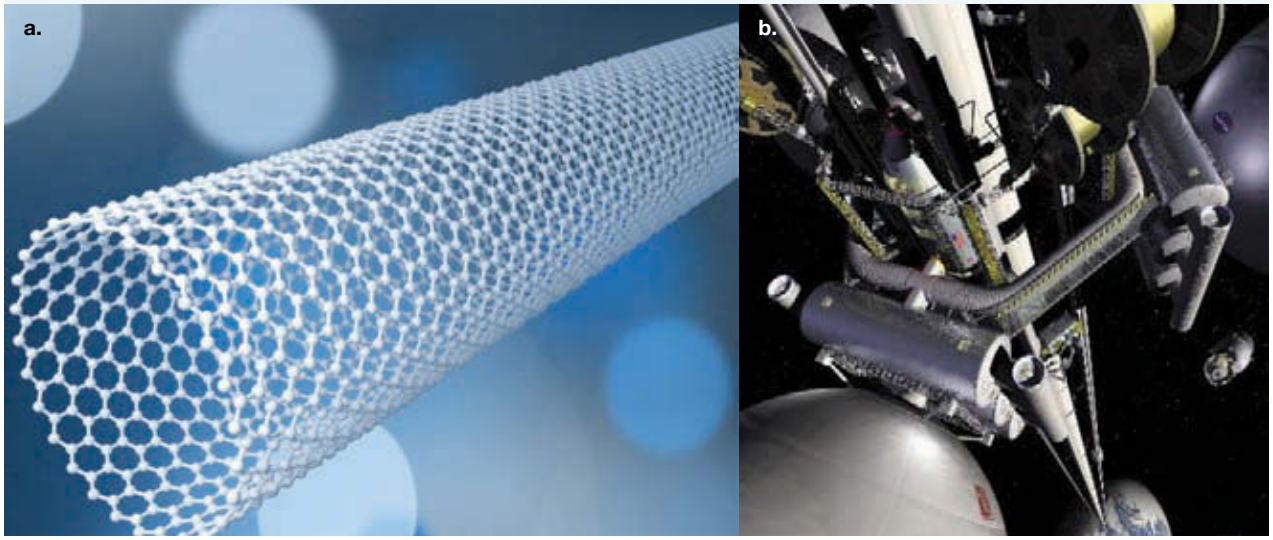

FIGURE 9.31 **a.** Carbon nanotubes **b.** A conceptual model of a space elevator

Scientists at the University of Texas in Dallas have developed a way to make carbon nanotube 'muscles'. These ribbons of tangled carbon nanotubes can act like artificial fibres in a robot, expanding and contracting to create movement. They are not only stretchy along their width, but also extremely stiff and strong along their length. Their ability to maintain these properties in temperatures ranging from about 196 °C to more than 1500 °C would enable robots with these nanotube muscles to function in extreme conditions.

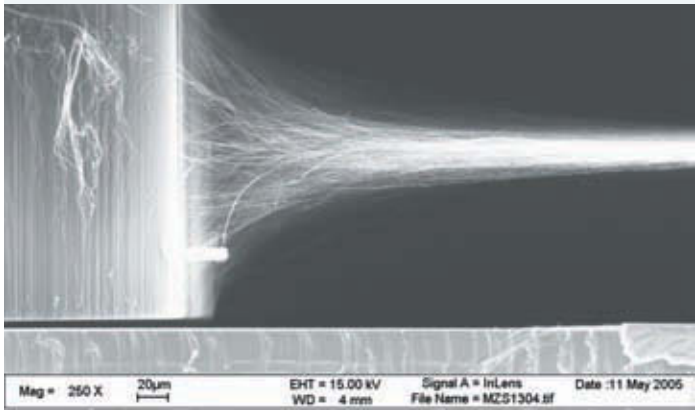

FIGURE 9.32 Carbon nanotube muscles

9.4.3 Nanowires

Carbon nanotubes initially started up as hollow tubes. A few years later, scientists formed the first **nanowires**, which are solid on the inside. Different strengths are produced, depending on how the fibres align once the sheets are rolled up. This affects their chemical properties to determine if they behave as metals or as semiconductors. Since they can be single, double or multi-walled forms, this can affect their overall strength, further affecting their versatility and impacting on how they would be applied.

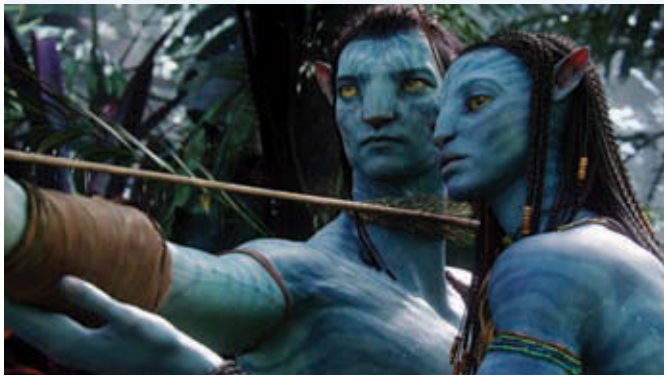

FIGURE 9.33 Is the reality on the planet Pandora possible on Earth?

Nanowires are used in a variety of ways in the fields of electronics and in robotics, as in the case of nanorobotics. Some nanowires make very good conductors and semiconductors, and their miniscule size allows millions of them to easily fit as transistors inside a single microprocessor. Imagine how fast the simple computer could become with this sort of technology.

In the movie *Avatar* (shown in figure 9.33), the indigenous people of the planet Pandora are connected into a network that links all elements of the biosphere. They are in tune with all other life forms on the planet, from phosphorescent plants to pterodactyl-like birds.

On Earth, we have a parallel interconnected ecosystem similar to that in the movie. Some researchers suggest that sulfur-eating bacteria living in the muddy sediments of the sea floor are connected by a network of microbial nanowires. These scientists suggest that these fine protein filaments are involved in shuttling electrons back and forth, allowing these communities of bacteria to function as one super-organism. Lars Peter Nielsen of Aarhus University in Denmark and his team have discovered evidence that may support this controversial theory, which he calls electrical symbiosis.

Could this idea inspire the development of another type of communication technology? Will we be connected to each other and possibly other life forms by implanted nanoparticles or nanobots? Could we also be connected to the **abiotic factors** in our environment, being sensitive to their needs and changes? Would such an interconnected ecosystem where we are all in tune with each other and our biosphere help us look after our planet better? Will it save us from extinction?

ACTIVITY: The science of *Avatar*

a. Watch the movie *Avatar* and evaluate the accuracy or plausibility of the science within it.
b. Discuss ideas that the movie inspires for possible scientific research.

Biosensors

Nanowires and nanotubes are used to make biosensors more sensitive in identifying the markers they are meant to find. When placed in living organisms, these sensors are able to detect enzymes or antibodies to help with diagnosis. Diabetics often use biosensors to monitor their blood glucose levels throughout the day. Similarly, DNA biosensors quickly and economically recognise nucleic acid sequences when testing for genetic and infectious diseases.

Biosensors not only have a variety of applications in the medical industry, but are also useful in the food industry and in quality-control processes. As an example, they are used to measure carbohydrates, acids and alcohols in a food product and to check the fermentation of particular food products such as beer and yogurt.

nanowires extremely thin wires on the nanoscale
abiotic factors the non-living things in an ecosystem

When coupled with nanomaterials such as carbon nanotubes and nanowires, these biosensors become even more powerful. Nanosensors are more sensitive towards the substances they are looking for and detect them more rapidly. Their capabilities are enhanced because carbon nanotubes and nanowires help the biosensors develop a very high surface-area-to-volume ratio, making them invaluable tools in crime detection, drug development and industrial processes, and in the manufacture of pharmaceuticals and replacement organs.

9.4.4 Nanobots

Nanowires may also play an important role in nano-size devices like nanorobots. Doctors could inject nanorobots (or **nanobots**) to then easily swim around the body to targeted areas. Due to their miniscule size, they would be able to get into the tiniest vessels inside the body, such as the inside of the eye to deliver targeted treatments to very specific sites. Cancer treatments would also start to look very different from what is currently practised.

Some nanobot designs have on-board power systems, which would require structures like nanowires to generate and conduct power.

Researchers have also found a way to build extremely small sensors and infra-red cameras. In fact, scientists in Germany have created a camera so tiny it can be injected into the body through a syringe and take high-quality images of tissue just 3 millimeters from the lens. They were able to 3D print a three-part lens the size of a grain of salt, and attach it to the end of a fibre-optic cable the width of two human hairs. The researchers say the device could be injected into hard to reach areas to photograph tiny spaces such as the inside of an organ. Many surgeries and treatments would be forever changed with this sort of technology.

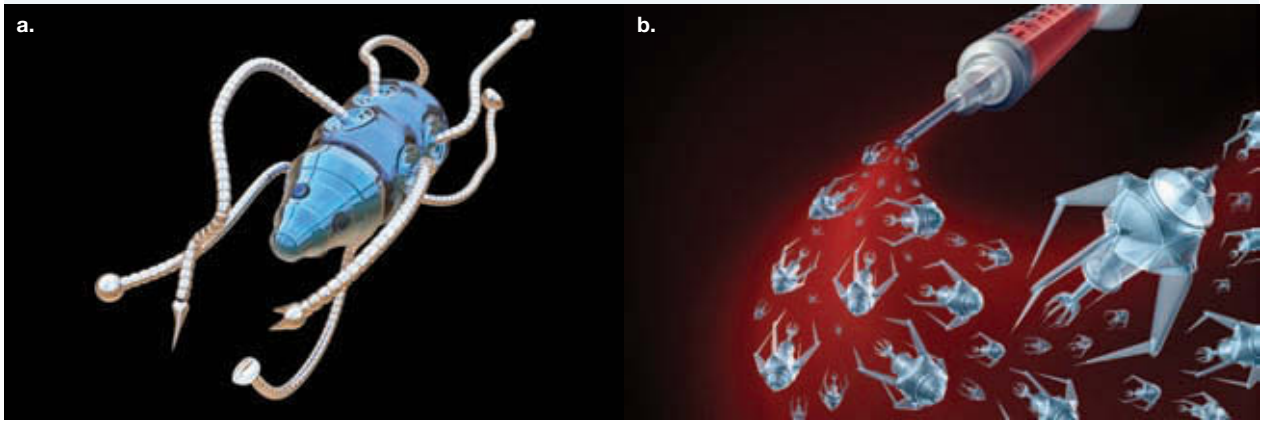

FIGURE 9.34 **a.** An example of a nanobot **b.** An artist's impression of what a medical nanobot may look like

Nanotechnology enables us to create and use materials and devices that work at the level of molecules and atoms. Imagine minuscule machinery that could be injected to perform surgery on your cells — from the inside! These nanomachines, or nanobots, could:

- be programmed to seek out and destroy invaders such as bacteria, protozoans or even your own cancerous cells
- cruise through your bloodstream to clear plaque from your artery walls before it has a chance to build up, reducing the chance of heart attacks and strokes
- be programmed to repair telomeres and prevent ageing of cells, act as antioxidants destroying dangerous free radicals and repair DNA mutations. Perhaps they could even stop us from growing old? Does nanotechnology hold the secrets of our immortality?

on Resources

Video eLesson Nanobot (eles-4284)

Weblink Nanobots propel through the eye

nanobots miniscule sized robots on a nanoscale that can be used in medicine

9.4.5 Nanospiders

Let's hope that you don't have a fear of spiders, because one day they might be crawling through your body to deliver a drug directly to specific cells or kill cancerous cells. Scientists have created microscopic robots that look like spiders and are about 100 000 times smaller than the diameter of a human hair. These spider-bots can walk, turn and even create products of their own. Their body is made out of the protein streptavidin; attached to it are three legs of DNA and a fourth leg acting as an anchoring strand.

elog-0621

INVESTIGATION 9.3

Making a spider-bot

Aim

To create a model of a nanobot using a spider-bot

Materials

LEGO blocks, including motorised pieces

Method

1. Research the technology used to make spider-bots and nanobots move.
2. Construct your own spider-bot robot that can move using motorised LEGO or LEGO Technic.
3. Film your spider-bot moving.

Results

1. Draw a clear, labelled sketch of a nanobot.
2. Write down your observations of your spider-bot's movement.

Discussion

1. Explain how your spider-bot moved.
2. Would this work in a similar way on a nanoscale?
3. What limitations were there in your model?
4. Outline any improvements that you might make to improve the movement in your model.
5. Explain how you controlled the motion of your spider-bot.

Conclusion

Summarise your findings from the investigation and how you designed a spider-bot.

Remote-controlled power pistons

Scientists have built nanoscopic DNA pyramids that respond to different chemicals by changing their shape. They suggest that these structures could be used as motors for nanoscale robots.

9.4.6 Nanocells

Scientists have already designed artificial cells. One of these is an artificial red blood cell. These tiny machines carry stores of oxygen and carbon dioxide with sensors to detect levels of these gases. When levels of oxygen are low they release oxygen, and when carbon dioxide levels are high they absorb carbon dioxide. These artificial cells are around 200 times more efficient than our current red blood cells; this may allow us to swim underwater or sprint for 15 minutes without needing to take a breath. If they were available and you could purchase them, would you use them?

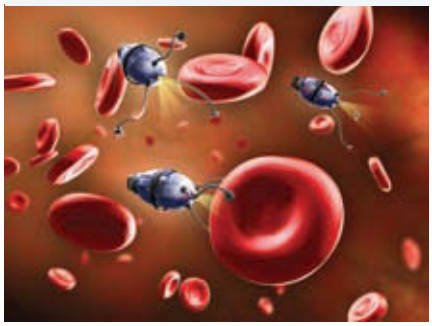

FIGURE 9.35 Nanotechnology probes treating red blood cells

9.4.7 Death-delivering dendrimers

Nanoparticles around the size of 0.1–100 nm — small enough to pass through our cell membranes — are being developed to deliver drugs directly to cancer cells. The basic structure of such nanoparticles is called a **dendrimer**. Scientists have attached folic acid, methotrexate and a fluorescent dye to dendrimers. Folic acid is essential in cell division, and as cancer cells are actively dividing, they have a high demand for it. The folic acid in the nanoparticle acts as bait to attract the cancer cells. Methotrexate is a drug that kills cancer cells. When the cancer cells accept the nanoparticle, the methotrexate poisons the cell, killing it. The fluorescent dye allows the process to be monitored. The size of these dendrimers allows them to be filtered out of the blood by the kidneys and eventually excreted in urine.

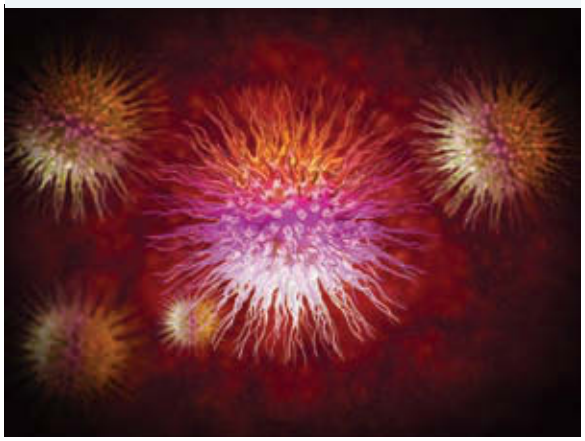

FIGURE 9.36 Dendrimers floating with cells

9.4.8 Nanomusic

Do you have musical genes? Can you hear your own personal symphony of life? Researchers at Project Evolution have converted the language of DNA and proteins into music. The pattern in the music of Huntington's disease, a triplet repeat disorder, shows up as a repeated musical theme. The tones and rhythms hint at the code behind the music. The building blocks of proteins (amino acids) have different tones. For example, hydrophilic (water-loving) amino acids have a lower note than hydrophobic (water-hating) amino acids.

on Resources

Weblinks The sounds of nanotechnology
Translating proteins to music
Making music from proteins

dendrimer branched molecules that make up certain nanoparticles

9.4.9 Nanoscaffolds

Nanoscaffolds could be implanted into different parts of the body to encourage the regrowth of damaged tissue (as shown in figure 9.37). An example use of this could be to encourage nerve tissue to regrow optic nerves. Your optic nerve connects your eye to your brain. It can be severed by a traumatic injury (such as in a car crash) or damaged by glaucoma causing excessive pressure in your eyeball. These traumas can lead to vision loss. By using nanoscaffolds like a garden trellis, the growth of axons of optic nerve cells could be encouraged so that the communication gap could be bridged.

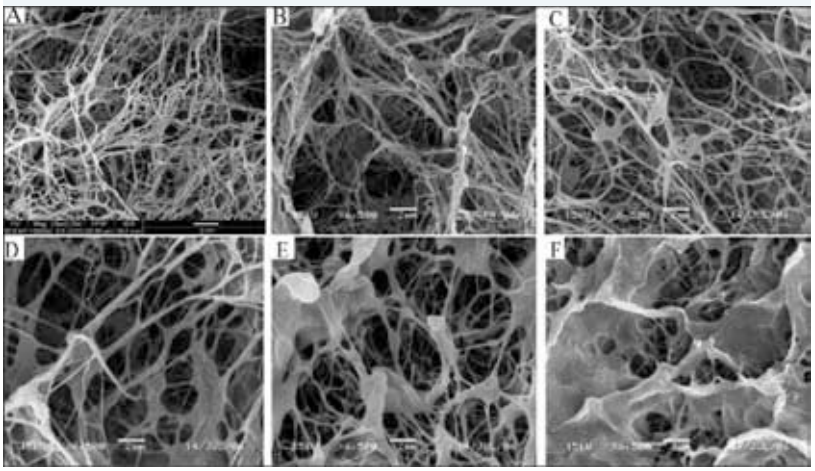

FIGURE 9.37 SEM pictures of nano-scaffolds

9.4.10 Nanofactories

What will future production factories look like? Imagine millions of tiny robots working together on an invisible, submicroscopic production line. They could not only assemble almost anything and do it atom by atom, but also be programmed to make more of themselves! If you have watched *Star Trek*, maybe this is the technology that they use to generate their clothing and food supplies. Is this yet another example of fiction becoming fact?

Smart stuff

How about wearing clothing that literally reflects your mood? Or your wallpaper or lighting changing colour with mood changes or programming? Intelligent fibres, interactive textiles and smart fabrics that have been created with nanotechnology may change colour in a flash.

What if 'one size fits all' really was the case? Imagine shoes that instantly changed shape to mould perfectly around your feet and clothing that changed texture or shape to match your environmental conditions.

Consider the effects of paint that has musical nanomachines mixed into it. After putting this paint onto your walls or furniture, you could then program it to produce music, tones or vibrations to suit your moods.

9.4.11 Tiny but tough

Imagine a car, train or plane made of diamond and just as strong as current models but 50 times lighter. This type of material was a reality in the movies in the *Lord of the Rings* trilogy. In the world those movies created, a material known as mithril had similar properties, and was lighter and stronger than usual armour.

Nanotechnology may be used to rearrange carbon atoms into an inexpensive workable diamond material. This may lead to the production of a car so light that you could pick it up and carry it!

The vibranium used in Marvel comics and the Marvel cinematic universe has a similar properly. In fact, the company Hyperloop Transportation Technologies has created their own carbon fibre material, which they have aptly named Vibranium. They claim this material is lighter and tougher than most metals. While this is not quite the vibranium that superheroes used, it shows how nanotechnology can be used to bring science fiction to life!

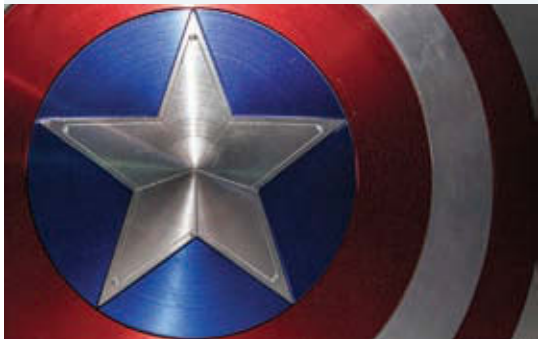

FIGURE 9.38 Can we make vibranium materials like the shield of Captain America?

ACTIVITY: Create your own TV episode

Many science fiction and fantasy stories and shows include ideas based on nanotechnology. Examples include the Borg in *Star Trek: The Next Generation* and the Replicators in *Stargate: SG-1*.

a. Watch a science fiction TV show and evaluate the plausibility of the science within it.
b. Suggest your own story for another episode in one of these shows.
c. Use puppets or multimedia to share your story with others.

on Resources

eWorkbook	Killer-bot (ewbk-5070)
Video eLesson	Nanofabrication centre (eles-4285)
Weblink	Vibranium in the real world
assesson	Additional automatically marked question sets

9.4 Exercise

learnON

To answer questions online and to receive **immediate feedback** and **sample responses** for every question, go to your learnON title at www.jacplus.com.au.

Select your pathway

LEVEL 1	LEVEL 2	LEVEL 3
Questions	Questions	Questions
1, 3, 4, 6, 11	2, 5, 8, 12, 15	7, 9, 10, 13, 14, 16

Remember and understand

1. State how many nanometres are in one metre.
2. Suggest why it is difficult to know what all of the potential applications of nanotechnology will be.
3. Identify examples of other technologies with which nanotechnology is being combined.
4. Describe possible medical applications of nanomachines or nanobots.
5. Describe a potential application of the following.
   a. Nanoscaffolding
   b. Nanowires
   c. Nanotubes
6. Provide an example of an artificially designed cell and how it could be used.

Apply and analyse

7. If a form of electrical symbiosis (such as that seen in *Avatar*) or some other type of interconnectedness between individual life forms and the biosphere could exist on Earth, suggest implications of this for survival.
8. a. Compared with the diameter of a human hair, how big are the nanospiders developed by scientists to destroy cancerous cells?
   b. Describe two other possible uses for nanospiders and outline what features would allow for this.
9. Research and describe a use for nanoscopic DNA pyramids that can be triggered to change shape by responding to different chemicals.
10. a. Describe how dendrimers can be used to kill cancerous cells.
    b. Suggest an effect that dendrimers may have on other cells in the body.
11. Suggest why research, development and potential applications of nanotechnology may need to be regulated.

Evaluate and create

12. If dendrimers used to treat diseases are excreted in urine, explain what happens to them after excretion. Suggest the ecological consequences that should be considered.
13. a. Describe the sorts of research being undertaken on the safety of using nanotechnology.
    b. Describe who is regulating nanotechnology and who is determining the safety of this technology. Write a report summarising this and describe the criteria used for determining safety.
14. a. Suggest why the pattern in the 'music' of Huntington's disease shows up as a repeated musical theme.
    b. Research another genetic disease and describe (or record) the expected pattern of the music.
15. Nanospiders have drawn huge interest because they are able to sense their environment and react to it. Research online to find out how this is achieved. Report on how this process occurs.
16. a. Research five properties of carbon nanotubes that make them a useful material.
    b. Explain three examples where carbon nanotubes are currently being used. Consider such factors as the area or industry they are being used in, what their function is, what property makes it useful in this application and how it works.
    c. Design a product that uses carbon nanotubes, outlining its potential use.

Fully worked solutions and sample responses are available on your digital formats.

9.5 Stem cells

LEARNING INTENTION

At the end of this subtopic you will be able to distinguish between different types of stem cells and describe the ethical considerations around their use.

9.5.1 Introduction to stem cells

Stem cell therapy is a real buzzword in many facets of our world today. What are they and why all the hype?

First off, stem cells are 'blank cells'. In the general sense, they are blank because no instructions have yet been passed onto them. They are free to become more specialised once they receive the instructions needed to program them. While all stem cells are generally the same, the way they are cultivated and their sources are different, making this a controversial treatment option involving many differing opinions.

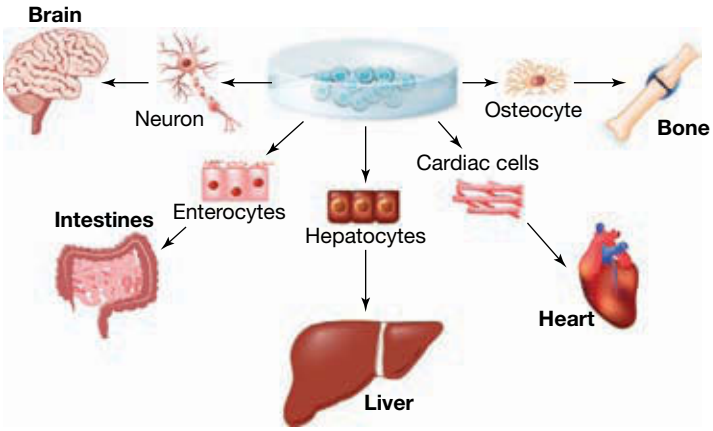

FIGURE 9.39 Stem cells can differentiate into many cell types.

Types of stem cells

Stem cells can be divided into categories based on their ability to produce different cell types.

- **Totipotent stem cells** can give rise to all cell types (including the placenta during embryonic development).
- **Pluripotent stem cells** can give rise to most cell types but are not as versatile as totipotent cells.
- **Multipotent stem cells** can give rise to only certain cell types (for example, various types of blood cells) but are more limited in what they can become.

The main sources of stem cells for therapeutic use are as follows.

- **Embryonic stem cells** are collected from a human embryo that is three to five days old and are cultivated through a process of in-vitro fertilisation or IVF.
- **Adult stem cells** (non-embryonic) are stem cells obtained from the developed organs and tissues of an individual (including infants and children). Since they have already been programmed to specialise in a particular function, they are not as flexible as embryonic stem cells and cannot differentiate into as many types of cells. A common example of adult stem cells is hematopoietic stem cells, which are found in the bone marrow. These cells make new red blood cells, white blood cells and other types of blood cells.
- **Induced pluripotent stem cells** (iPSCs) are a more recent scientific discovery. This type of stem cell comes from cells in adults that have already been programmed to take on a particular function. Scientists are able to genetically reprogram the cells so they can behave like embryonic stem cells — which are in a 'blank' state ready to be reprogrammed into whatever way they are needed.
- **Cord blood and amniotic stem cells.** Cord blood stem cells are harvested from the umbilical cord shortly after a baby is delivered. These can be temporarily frozen in cells banks so they can be used in the future. To date, they have been used to successfully treat children with blood cancers such as leukemia and genetic blood disorders. Amniotic stem cells come from the amniotic fluid surrounding a baby prior to its birth. More research is needed to better utilise these cells.

totipotent stem cells stem cells that can give rise to all cell types

pluripotent stem cells stem cells that can give rise to most cell types

multipotent stem cells stem cells that can give rise to only certain cell types

Uses of stem cells

Stem cells are generalised **somatic cells** taken from anywhere in the body. They do not include reproductive cells. In the right conditions, whether in the body or through special treatment in the laboratory, they mature to become highly specialised cells able to perform particular functions. For example, stem cells are able to become skin cells, heart tissue cells or muscle cells. In adults, stem cells can be found in three main areas. These are the bone marrow, adipose or fat tissue, and blood. As mentioned, stem cells can also be derived from the blood of the umbilical cord shortly after a baby is born.

Under the right conditions, whether in the body or in a laboratory, stem cells divide to form more cells, called daughter cells. These daughter cells either become new stem cells (through a process of self-renewal) or become specialised cells (through differentiation), taking on a more specific function.

As an example, a stem cell starts off as a cell and then when it is ready differentiates to become a liver cell, which now has a more specialised function in the liver working collaboratively with other liver cells.

Stem cell therapy holds much promise in assisting patients with a range of conditions, such as:

- spinal cord injuries
- type 1 diabetes
- Parkinson's disease
- Alzheimer's disease
- heart disease
- stroke
- burns
- osteoarthritis.

Known as regenerative medicine, healthy cells can replace diseased ones. Stem cell transplants are able to treat and potentially cure certain types of cancers, such as leukaemia, lymphoma or multiple myeloma.

somatic cell any cell of the body except sperm and egg cells

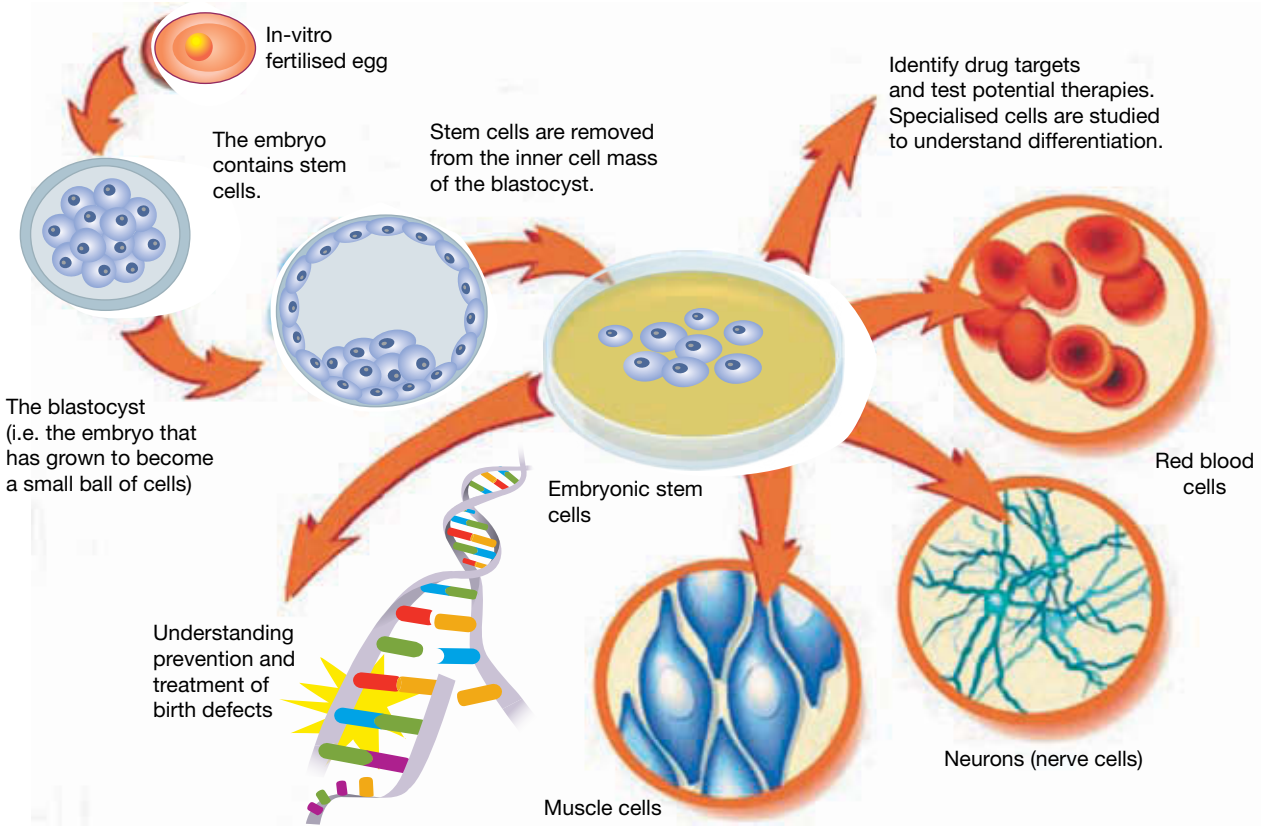

FIGURE 9.40 How stem cells are used

9.5.2 Stem wars

What's the stem of the trouble? Why are people arguing about stem cells?

In 1998, it was first reported that a researcher from the University of Wisconsin had found a way to isolate cells from the inner mass of an early human embryo and develop the first embryonic stem cell lines. The stem cell issue had entered the public arena.

Stem cells are important because they are so versatile. They have the ability to differentiate into many different and specialised cell types. They may differentiate into blood cells, bone cells, heart cells, liver cells, nerve cells or skin cells. This ability makes them invaluable in the treatment and possible cure of a variety of diseases.

ACTIVITY: Debating stem cell research

Research aspects of stem cell research and put together an argument for or against the research and its applications. Find a class member with the opposing view and present your key points to each other. Ask questions to probe any statements that you do not understand or would like to clarify. Construct a PMI chart to summarise your discussion.

An ethical dilemma

The source of embryonic stem cells raises many ethical issues. Embryonic stem cells can be taken from spare human embryos that are left over from fertility treatments or from embryos that have been cloned in the laboratory. Some say that this artificial creation of an embryo solely for the purpose of obtaining stem cells is unethical. The fate of the embryo has also caused concern. In the process of obtaining stem cells, the embryo is destroyed.

Some parents have decided to have another child for the sole purpose of being able to provide a diseased or ill child with stem cells. In this case, the blood from the umbilical cord or placenta is used as a source of stem cells. Some suggest that this is not the right reason to have a child and that children should not be considered as a source of spare parts for their siblings.

Comparatively, adult stem cells create fewer ethical concerns; however, the potential for their use is much more limited.

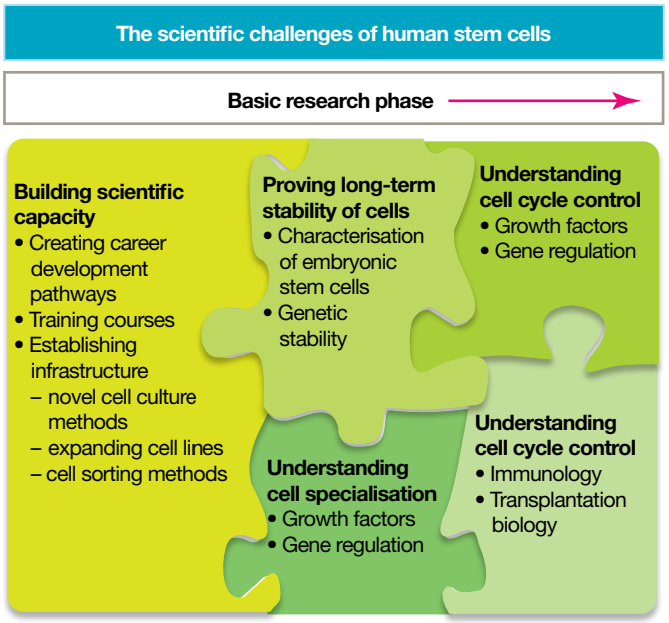

FIGURE 9.41 Research in human stem cells faces a number of scientific challenges.

DISCUSSION

In your team, discuss the following questions to suggest a variety of perspectives.

a. Is it morally acceptable to produce and/or use living human embryos to obtain stem cells?

b. Each stem cell line comes from a single embryo. A single cell line allows hundreds of researchers to work on stem cells. Suggest and discuss the advantages and disadvantages of this.

c. If the use of human multipotent stem cells provides the ability to heal humans without having to kill another, how can this technology be bad?

d. Parents of a child with a genetic disease plan a sibling whose cells can be used to help the diseased child. Is it wrong for them to have another child for this reason?

9.5.3 Endogenous stem cells

Most research so far has been on creating stem cells from embryos or adult tissues in labs and manipulating their development using chemical growth factors and implanting them where needed. But another way might be possible: awakening our bodies' own **endogenous stem cells** to achieve natural regeneration. Imagine being able to regrow entire lost limbs, as some amphibians can!

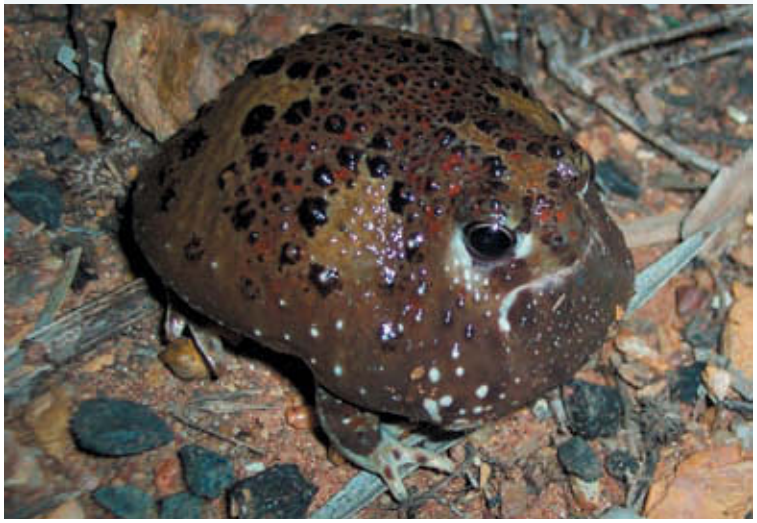

FIGURE 9.42 The study of frogs in the *Notaden* genus could be used to design a glue to attach lost limbs.

Scientists at CSIRO are studying Australian frogs and their ability to produce a sticky glue-like substance. These frogs, from the genus *Notaden* (shown in figure 9.42), produce this substance as a protective measure against predators. The CSIRO scientists want to mimic the design of this glue so that they can produce a medical adhesive that could be used to repair damaged cartilage, close up wounds, and bond tendons and bone. Could their research also provide us with a substance to help us stick in our replacement spare parts?

endogenous stem cells adult stem cells that are tissue-specific

ACTIVITY: Class debate

In a debate, there is no right or wrong answer. The two sides discuss the advantage of their stance and its benefit to different members of a society. What is important in a good debate is the quality of your and your team's arguments. The side with the stronger argument is usually able to persuade people to their way of thinking.

As a class, stage a stem cell debate where the affirmative side is for government funding and the other, negative, side is against the funding of stem cell research.

Topic: *Should the Australian government fund embryonic stem cell research?*

To help with your debate, each member of both teams must take on the role of one of the following characters according to the side they are arguing.

TABLE 9.1 Characters in a stem cell debate

Affirmative — for funding	Negative — against funding
Ivy Chamberlaine, type 1 diabetic	Thomas Graham, 30 year old who was conceived through IVF
Stewart Albright, cystic fibrosis patient	Tracey Gallagher, representative of the World Health Organization
Professor Adrian Adler, stem cell researcher	Judy Short, nurse
Patrick Chan, politician for the Liberal Party	Kyle Thomas, devout Christian

Allow sufficient time to plan your arguments. A debate has four rounds, with each speaker having between four and five minutes to speak. Your teacher will decide how many debates the class will engage in.

9.5.4 Grow it back

Want to grow back some missing body parts or create spares? Researchers are racing to create skin, cartilage, heart valves, breasts, ears and other body tissues in tissue-engineering laboratories. Some burns victims have had uninjured skin shaved off their bodies and grown in laboratories, while others have had pre-grown skin grafted onto their bodies.

Many animals are lucky enough to self-repair and grow back new limbs or body parts.

- Deer can resprout as much as 30 kilograms of their own antlers in as little as three months.
- Zebrafish are able to regrow their hearts.
- Flatworms can regenerate their own heads.

Unfortunately, humans do not possess magic regenerative 'superpowers'. (Although at the cellular level, new cells are constantly being made to replace dead ones.) Stem cell research has given scientists the tools needed to begin cultivating a range of small-scale human organs known as 'organoids', such as minibrains and minihearts.

Minibrains

American researchers have recently lab-grown a brain the size of a pencil eraser using skin cells. The lab-grown brain is structurally and genetically similar to the brain of a five-month-old human fetus. This organoid has functioning neurons that carry nerve signals, just like the axons and dendrites of a 'normal' brain.

Minihearts

Using similar technology, reearchers have programmed stem cells to develop into heart muscle and connective tissue, and then organise into tiny chambers that 'beat'. The connective tissue secures the miniheart to the Petri dish, while the muscle fibres 'beat'. Professor James Hudson, an Australian associate professor of bioengineering, produces minihearts on a mass scale, having already created 20 000 of them. These minihearts are used to study diseases, screen new drugs (through seeing how the minihearts respond to them), and to investigate heart development and repair. Given that cardiovascular disease kills an average of 23 Australians every single day, it is easy to see how useful minihearts are to the cultivation of human heart tissue.

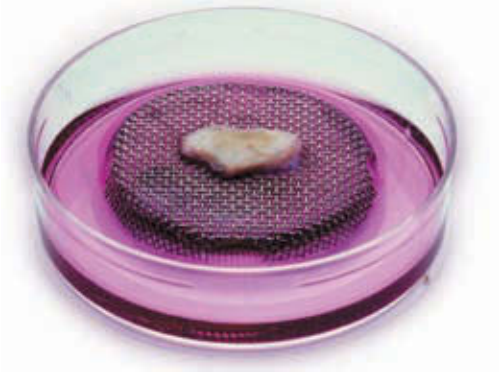

FIGURE 9.43 Reconstructed skin tissue

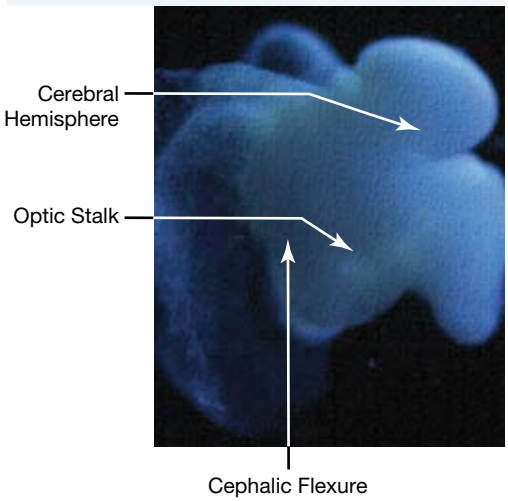

FIGURE 9.44 A minibrain grown in a lab

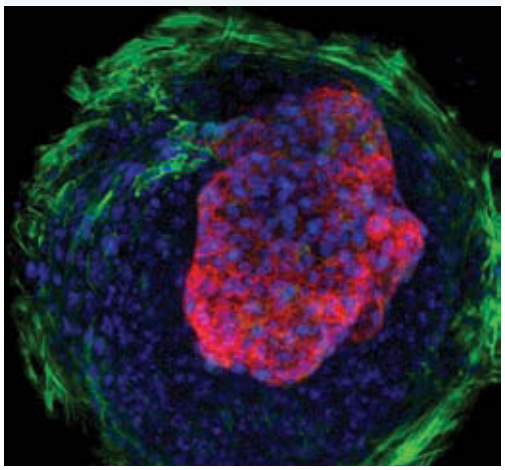

FIGURE 9.45 A miniheart grown in a lab

on Resources

Weblink Scientist mass produces minihearts

ACTIVITY: Designing the human of the future

Design a futuristic human. Give reasons for your changes to the original human design and present your information in a poster.

How do we grow these new tissues?

One method used to grow new tissues involves the injection of synthetic proteins that induce tissue to grow and change. These proteins give messages, depending on the combination, to make more fat or bone. Using these methods, spare parts could be grown on-site, or grown elsewhere and transferred later. Some would need surgery for shaping, others would grow using scaffolding (such as freeze-dried joints or cartilage) to provide the required shape.

Imagine a future in which injection of growth proteins into areas where a person is missing a body part would enable bone, joints, fat, tissue, nerves and blood vessels to grow. Imagine being able to grow an ear, joint, nose or finger for immediate use or as a spare! Or even a beating heart. Some examples of the amazing ability to grow new tissue by various scientists are shown in figures 9.46, 9.47, 9.48 and 9.49.

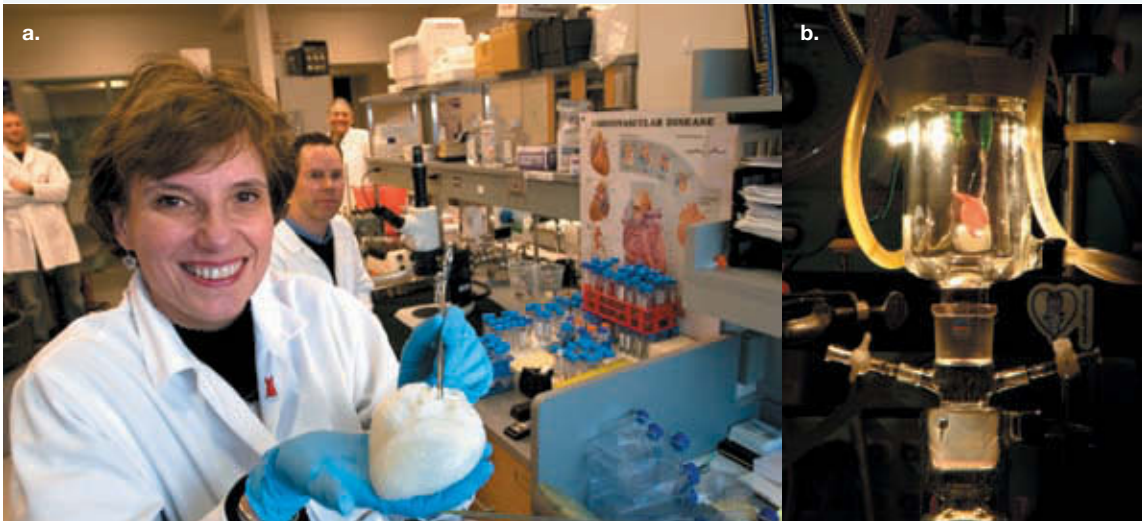

FIGURE 9.46 a. Cardiac researcher Doris Taylor has revived the dead. The process involved rinsing rat hearts with a detergent solution to strip the cells, until all that remained was a protein skeleton of translucent tissue — a 'ghost heart'. She then injected this scaffold with fresh heart cells from newborn rats and waited. **b.** Four days later, she saw little areas beginning to beat. After eight days, the whole heart was beating.

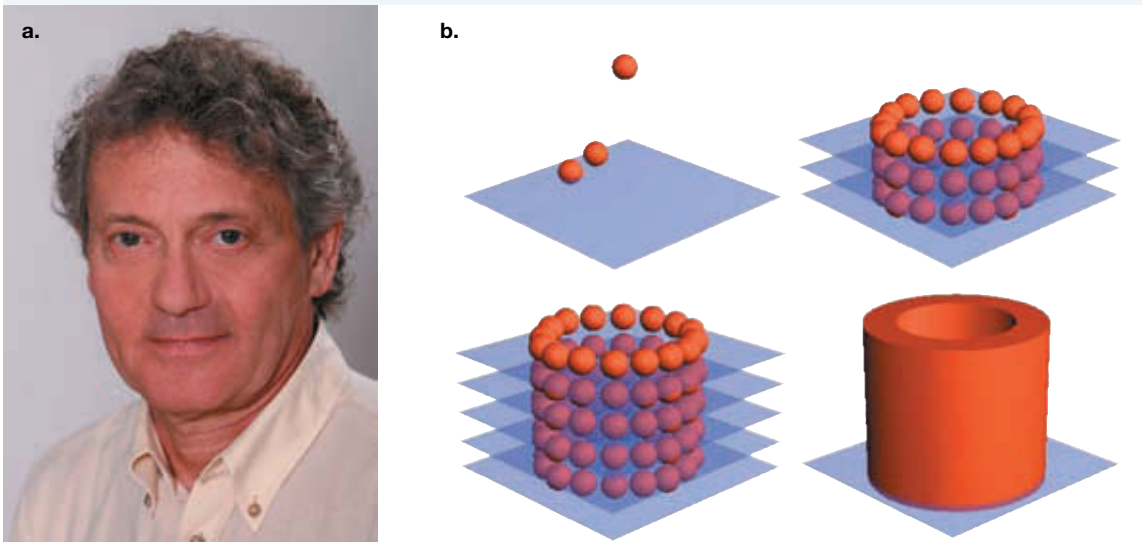

FIGURE 9.47 a. Gabor Forgacs, a tissue engineer at University of Missouri, is making blood vessel networks by using a 3D printer to print them out. **b.** He cultures three types of blood vessel cells and then loads them into a fridge-sized bioprinter that has been programmed with the pattern of the vessels to be printed.

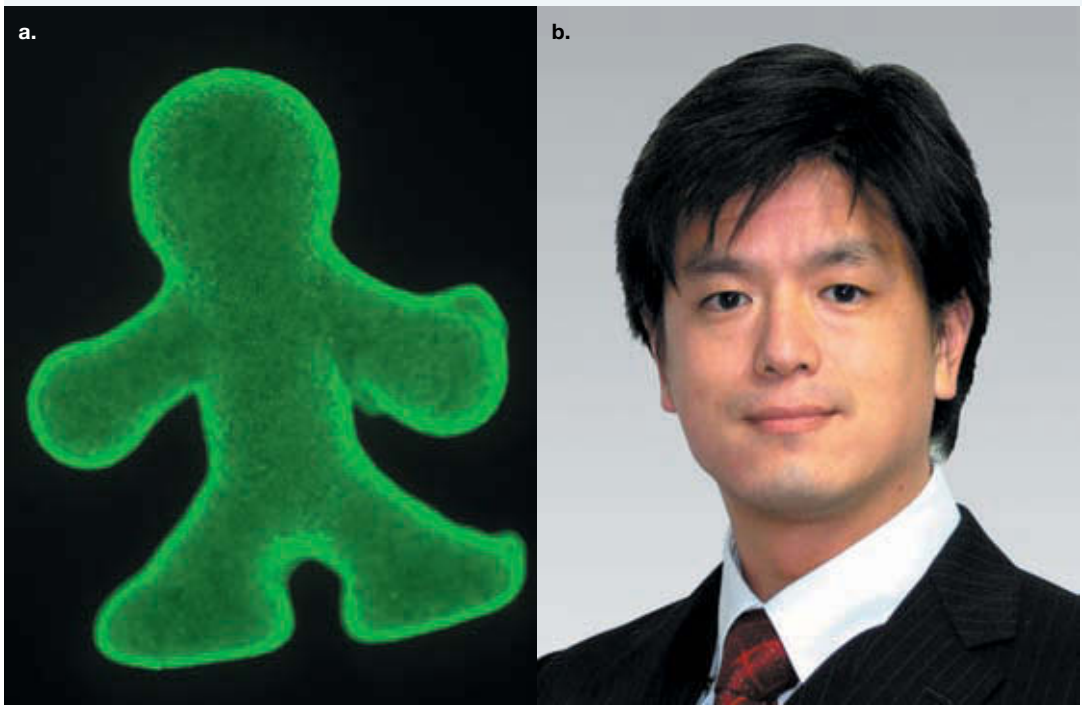

FIGURE 9.48 **a.** Bearing a resemblance to a jelly baby, a 'living doll' has been created from liver cancer cells. These cells are held in place by 100 000 capsules of collagen. **b.** Shoji Takeuchi's team built this figure so that drugs could be tested in conditions closer to those inside the body rather than in a dish.

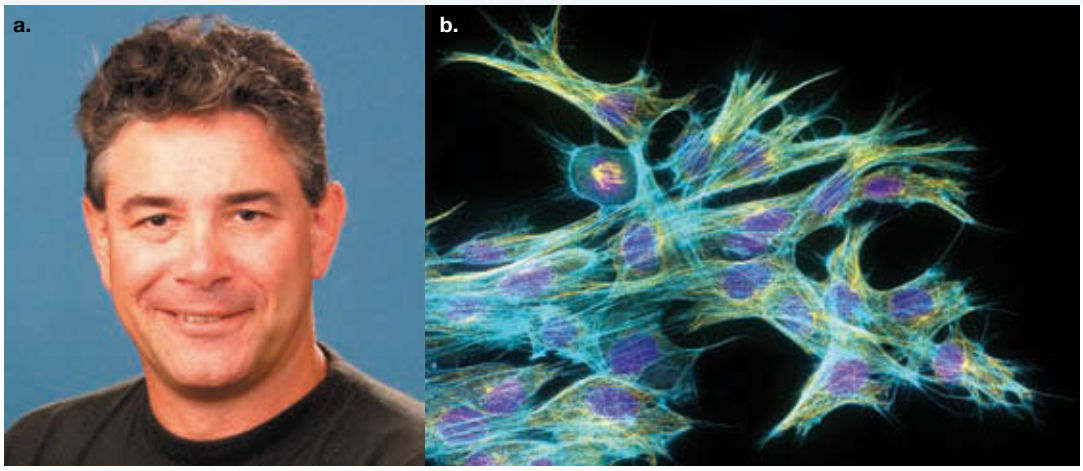

FIGURE 9.49 **a.** Keith McLean is a CSIRO scientist whose work involves the development of biomedical materials to replace, repair and regenerate damaged body parts. **b.** His research was focused on novel biomedical adhesives, ophthalmic biomaterials, bioactive scaffolds for cell therapy and platforms for the propagation of stem cells. This image shows mouse fibroblasts (cells of connective tissue).

9.5.5 Transgenics

Transgenic organisms result from combining the genetic information from organisms of two different species. Genetic information from Arctic fish, for example, has been added to tomatoes to make them frost resistant, and genetic information from a bacterium has been added to cotton and potatoes to give them resistance against certain insect pests. Do these altered organisms belong to the same species as those that are not altered? What other changes may result from these new DNA additions?

transgenic organism an organism with genetic information from another species in its genome

Recently, the Genetic Manipulation Advisory Committee (GMAC) approved the release of over 500 transgenic tomato plants into Queensland and Victoria. A gene has been added to these tomatoes so that caterpillars that would normally eat the tomatoes are killed if they eat the plants. It is hoped that this addition will reduce the amount of pesticide that needs to be used.

CSIRO scientists have modified potatoes by switching off the gene that causes cut or bruised potatoes to go brown. They have achieved this by copying the gene, reversing it and then replacing it in the potato plant. This technology could also be applied to other fruit and vegetables.

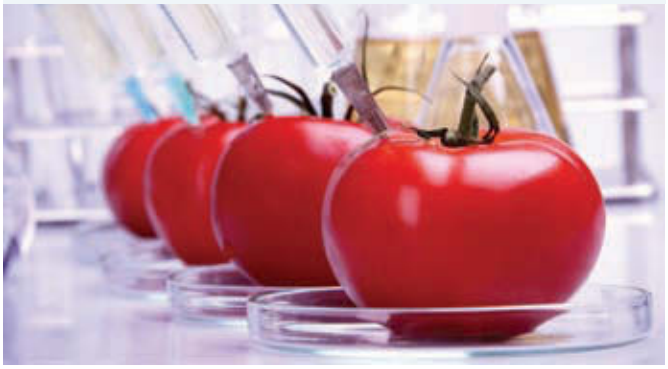

FIGURE 9.50 Killer tomatoes? Scientists are developing genetically modified tomatoes that contain edible vaccines. Diseases that are currently being focused on are Alzheimer's, cholera and hepatitis B.

9.5.6 Cloning around

Genetic engineering techniques enable the DNA in organisms to be altered to produce proteins and medicines that humans need. These techniques can also produce organs with minimal possibility of rejection for transplants. Cows have been genetically altered to produce more milk or leaner meat, and bacteria have had human genetic information added to them so that they produce insulin for diabetics and blood clotting factors for haemophiliacs. Cloning can then be used to produce these altered organisms in large numbers.

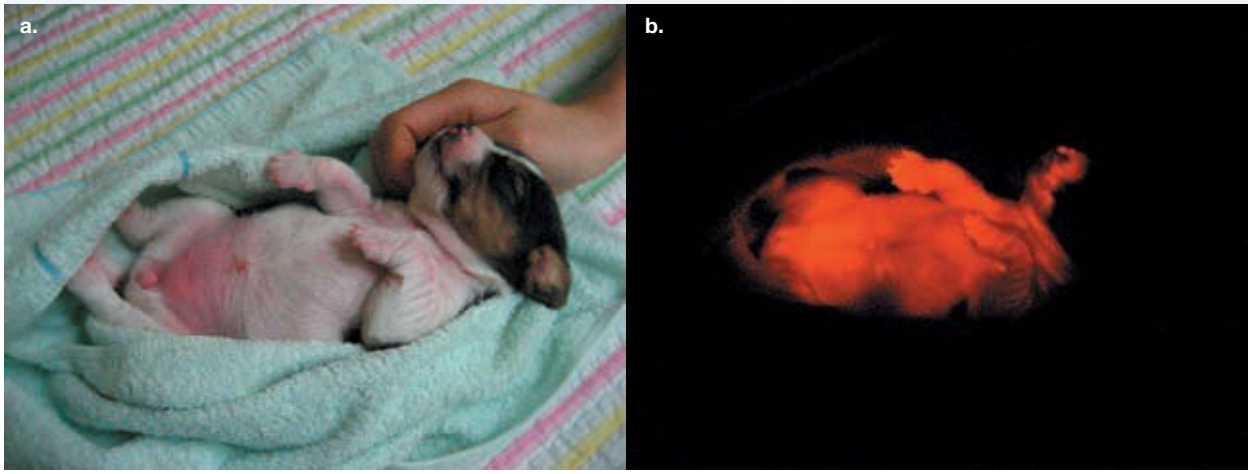

FIGURE 9.51 **a.** Ruppy, the world's first transgenic dog, **b.** glows under UV light.

Ruppy, shown in figure 9.51, is the world's first transgenic dog. She and four other cloned beagles have a gene that makes them glow under UV light. Dog fibroblast cells were infected with a virus that inserted the fluorescence gene into their nuclei. These nuclei were transferred into egg cells that had been emptied of their original nuclei; they were then implanted into surrogate mothers. In the future, the same technique could be used to clone dogs with genes for human diseases or knock certain genes out.

For all of its advantages, cloning may be considered a form of **asexual reproduction** because it does not involve the fusion of two cells. Although it may enable the production of large numbers of identical offspring, their similarities may lead to a decrease in biodiversity and reduce their genetic survival if they are exposed to unfavourable circumstances. The effect of the environment on the cloned individuals also needs to be considered, because genetic inheritance is not the sole factor in determining the **phenotype** of an organism.

asexual reproduction reproduction that does not involve fusion of sex cells (gametes)

phenotype the characteristics of an organism that result from the expression of genes, which may also be influenced by the environment

DISCUSSION

Imagine you are living in the future and your partner has asked you to have his or her children. You think that this is wonderful until you realise that he or she means clones. What would you say? Discuss this in a group.

on Resources

eWorkbook	The uses of stem cells (ewbk-5072)
Weblink	Stem cells
assesson	Additional automatically marked question sets

9.5 Exercise

learnon

To answer questions online and to receive **immediate feedback** and **sample responses** for every question, go to your learnON title at www.jacplus.com.au.

Select your pathway

LEVEL 1	LEVEL 2	LEVEL 3
Questions	Questions	Questions
1, 2, 4	3, 6, 8	5, 7, 9, 10

Remember and understand

1. Describe the difference between totipotent, pluripotent and multipotent cells.
2. Outline three reasons more ethical concerns exist around the use of embryonic stem cells than around the use of adult stem cells.

Apply and analyse

3. Find out how stem cell research is regulated in Australia and one other country. What are the similarities and differences of the regulations?
4. Research and describe the relationship between cloning and biotechnology.
5. If cloning takes over as the main form of human reproduction, sperm and eggs would no longer be essential.
   a. Suggest advantages and disadvantages of this. Give reasons for your suggestions.
   b. If 100 clones were made of a single individual, would they all look and act the same? Explain your answer.
   c. Suggest the evolutionary consequence that this may have on the human race.
6. Summarise the pros and cons of each of the following debates.
   a. The development of transgenic organisms
   b. The cloning of human tissues and organs
   c. Human DNA being inserted into other organisms
7. Investigate some of the following questions.
   a. Which inherited genetic diseases are potentially treatable with stem cells?
   b. How many different kinds of adult stem cells exist and in which tissues can they be found?
   c. Why have the adult stem cells remained undifferentiated?
   d. What are the factors that stimulate adult stem cells to move to sites of injury or damage?

Evaluate and create

8. Find out the requirements for space travel. Suggest how a human could be genetically engineered to be well suited to travelling in space.

9. SIS Consider the following transgenic organisms: tomatoes, potatoes, pigs, cows, fish, tobacco, cotton, bacteria. Select one of these organisms, find out the following information and present your findings in a report.
   a. How and why they were made
   b. Any biological, social, economic or ethical issues that may result from the change to the organism
   c. Your own comments on what you think and feel about these changes
10. Snuppy, the world's first cloned dog, was created by Hwang Woo-suk's team at Seoul University in South Korea.
   a. Find out more about Hwang's scientific achievements.
   b. Find out more about Hwang's research and the reason for his arrest and jail sentence. Were his actions justified? Justify your response.

Fully worked solutions and sample responses are available on your digital formats.

9.6 Moving to Mars

LEARNING INTENTION

At the end of this subtopic you will be able to outline the advances being made in the colonisation of Mars and in making Mars more habitable for humans to live there through terraforming.

9.6.1 To space and beyond!

Will humans one day venture out into space and colonise other planets? What new technologies will we need, not just to get there, but also to be able to survive and thrive?

H. G. Wells (1866–1946) was an extraordinarily powerful and imaginative storyteller. *The Time Machine* (1895), *The Island of Dr Moreau* (1896), *The Invisible Man* (1897), *The War of the Worlds* (1898) and *The First Men in the Moon* (1901) are some of his ingeniously creative stories. H. G. Wells had his own ideas on what life on Mars would look like and he incorporated these into his writings.

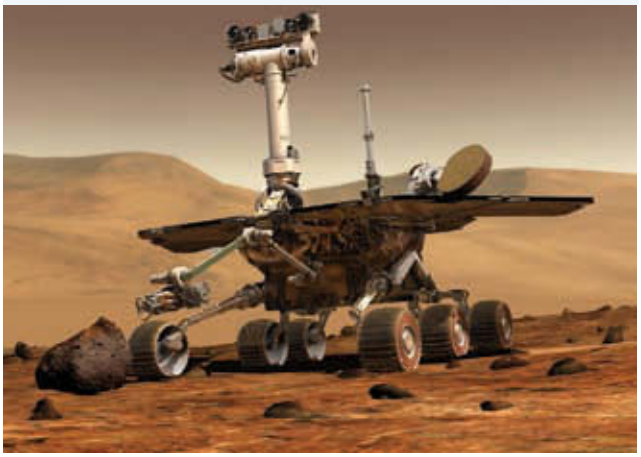

FIGURE 9.52 A Mars rover

No life has yet been discovered on Mars. This does not mean that it does not or has not existed. In 1997, new technologies enabled a data-collecting mission to begin to send large amounts of information back to Earth as to what Mars is really like — and if creatures similar to those from H. G. Wells's imagination really do glide across its surface!

Moving to Mars

Moving to Mars is fraught with many challenges. Before people move to Mars, they need to travel there. Mars is an average distance of 225 million kilometres away from Earth. This average distance varies because Earth and Mars orbit the Sun at different speeds.

Since Earth also orbits on the inside lane it travels a shorter distance than Mars does, causing it to circle the Sun more quickly. This means that any spacecraft departing to Mars needs to do so when the two planets are just prior to being aligned, providing a launch window every 26 months (just over two years).

The total journey time from Earth to Mars takes between 150 and 300 days depending on:

- the speed of the launch
- the alignment of Earth and Mars
- the length of the journey the spacecraft takes to reach its target.

If, on average, the trip takes approximately nine months, enough fuel needs to be on board to last the entire journey. Additionally, passengers need to be kept alive and entertained for the duration of the trip, because nine months is a long time to sit in a vessel looking at the vastness of space. Enough oxygen and food is also needed on board, as well as other essentials, and the travellers need to be healthy enough to deal with such a journey.

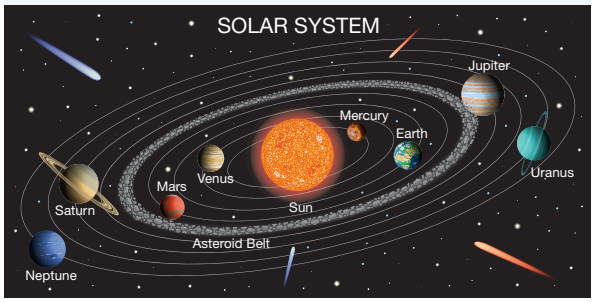

FIGURE 9.53 Travelling to Mars relies on it being closer to Earth in orbit

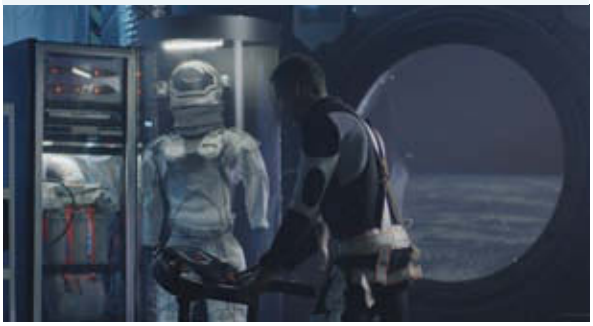

FIGURE 9.54 An astronaut running on a treadmill

The skillset of everyone on board needs to be varied to deal with emergencies as they arise, whether these are due to medical or technical issues — for example, something on the spacecraft malfunctioning. The ride would be extremely dangerous and expose passengers to intense amounts of radiation, not to mention that without gravity, muscles and bones degenerate quickly in space. To keep it in perspective, on average, astronauts need to exercise two hours per day to combat the negative aspects of space travel (as shown in figure 9.54). The equipment they use is different from what we use on Earth because, while lifting 100 kilograms on Earth may be a lot of work, lifting that same mass in space would be much easier. If astronauts do not exercise, their bodies will get weak, making it difficult for them to do any work.

ACTIVITY: Life on Mars in science fiction

Locate, read and summarise the similarities and differences between different science fiction novels about life on Mars or about Martians. Try reading Brian Aldiss's *The Forgotten Life*, Ray Bradbury's *Martian Chronicles*, Arthur C. Clarke's *The Snows of Mount Olympus* and *The Sands of Mars*, and H. G. Wells's *The War of the Worlds*.

9.6.2 The Red Planet

Throughout history, sky watchers have observed the bright red dot in the sky. Some believed that it was a sign of war or epidemics or, for some cultures, even the need for human sacrifice. Perhaps as a consequence of this, the Romans named Mars after their god of war. Other observers theorised that Mars held intelligent life, which had created canals to channel water to cities. H. G. Wells's *The War of the Worlds*, in which Martians attack the Earth, and Tim Burton's 1996 comedy *Mars Attacks* are two stories that use imagination and the science of their times.

Almost 30 Earth missions failed to get to Mars. In 1965, *Mariner 4* made the first successful attempt when it flew within 10 000 kilometres of Mars, transmitted back photographs of Martian meteor craters and revealed that the planet did not have a measurable magnetic field. About seven years later, the first soft landing was made by the Soviet probe *Mars 3*. This landing allowed the first television pictures to be sent from the surface of the Red Planet.

Spectacular 3-D colour images of the Martian surface were taken by the European Space Agency's probe *Mars Express* in 2004. These images showed gullies that appear to have been carved by water. Also in 2004, NASA landed two rovers, *Spirit* and *Opportunity*, on the Martian surface with the task of examining the chemical composition of rocks.

TABLE 9.2 Differences between Earth and Mars

	Earth	Mars
Atmospheric gases	77% nitrogen 21% oxygen 1% argon 0.038% carbon dioxide	95.32% carbon dioxide 2.7% nitrogen 1.6% argon 0.13% oxygen 0.03% water vapour 0.01% nitric oxide
Atmospheric pressure	1013 millibars (at sea level)	7.5 millibars (at sea level)
Gravity	2.66 times that of Mars	0.375 that of Earth (significantly less gravity)
Number of moons	1 (Moon)	2 (Phobos and Deimos)
Distance from the Sun	149 597 891 km	227 936 637 km
Equatorial radius	6 378 km	3397 km
Tilt of axis	23.45 degrees	25 degrees
Surface temperature	14 °C	–63 °C
Length of day	Just under 24 hours	24 hours, 37 minutes
Length of year	Just over 365 days	687 days
Largest volcano	Mauna Loa (Hawaii) 4169 m high above sea level, or 169 m above the ocean floor 121 km in diameter	Olympus Mons 22 km high 602 km in diameter
Polar caps	Permanently covered with water ice	Covered with a mixture of carbon dioxide ice and water ice

9.6.3 Move over red rover

Three rovers were scheduled to head to Mars in mid-2020 on three separate missions representing four different countries. Mars 2020 is a NASA mission, the purpose of which is to collect Martian samples that will one day be returned to Earth. ExoMars 2020 is a joint mission between Europe and Russia meant to look for signs of life by drilling deeper than before into the Martian surface, while China's Mars 2020 mission will be their first successful landing. At the time of writing, ExoMars has been rescheduled for 2022.

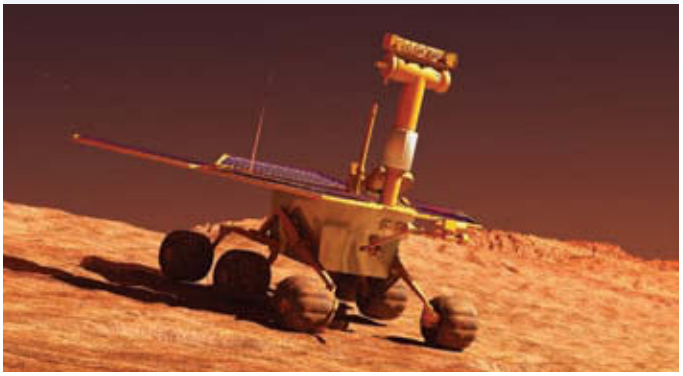

FIGURE 9.55 An example of a Mars rover, which shows the multi-panel solar array spread out like wings

Like the rovers before them, each is planned to be equipped with state-of-the-art equipment that can analyse molecules in rocks and soil to look for any signs of life on the Red Planet, both past and present. NASA's mission will also test equipment that could be used in a future mission in which humans travel to Mars.

If all three rovers land successfully and are able to return data to scientists on Earth, they will be the 9th, 10th, and 11th spacecraft to do so.

Rovers also face unique challenges while in space. The severe dust storms that occur often on Mars mean that any tiny gaps they have on their surfaces can easily become clogged up with fine particles of dust. This means they must be specially designed to withstand the climate there.

Since most of their energy relies on the Sun, they are equipped with a multi-panel solar array, spread out like wings, as shown in figure 9.55. The frequent dust storms mean their solar panels can easily be covered with sand, rendering them powerless until the next dust storms occur, when the winds will clear away the sand.

Rovers need to have other back-up sources of power; for example, radioisotopes such as plutonium. This type of energy source is called a multi-mission radioisotope thermoelectric generator, or MMRTG. This power system keeps the lithium-ion chargeable batteries energised and provides a continuous flow of electricity to all of the rover's components over the 1.5 Martian years (3 Earth years) it is meant to be operational. Additionally, the heat it generates keeps the rover's parts at ideal operating temperatures, ensuring it lasts as long as possible.

If we ever make it to Mars ourselves, we will need to come up with new strategies and technologies to survive the Martian environment. We will need to be able to leave our spacecraft and land vehicles. Specially designed spacesuits will need to provide us with a personal environment that supplies our nutrients, recycles our wastes, protects us from the outside and enables us to do what we want or need to do.

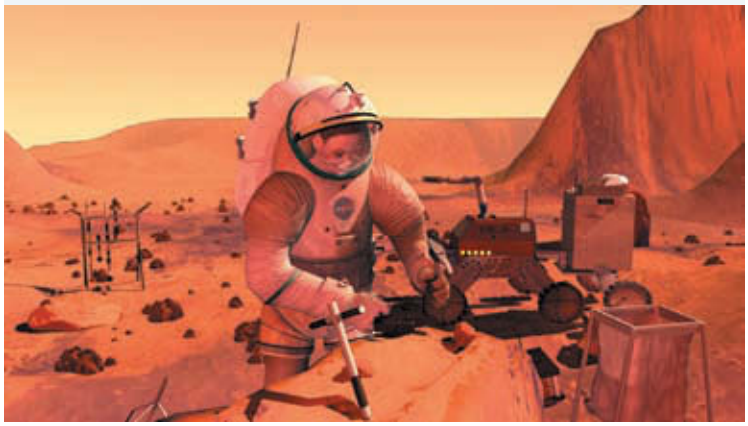

FIGURE 9.56 Mars exploration by humans is currently something we have yet to achieve. The following illustration shows what Mars exploration may look like.

Australian aerospace engineers are involved in the development of futuristic Martian spacesuits such as MarsSkin and mechanical counter-pressure (MCP) suits. MarsSkin suits are tight and elastic, contain an inner layer of lycra microfibres that transports heat and moisture away from the body, and include sensors to monitor hydration, heart rate and body temperature. Their tough outer layer provides protection against harsh environments. MCP suits have electronic polymer fibres within tight-fitting elastic material and use electricity to mould the suit to the human body. The extra pressure this suit provides reduces the chance of the wearer losing consciousness in the much lower Martian atmospheric pressure.

ACTIVITY: Designing nanobots for space exploration

Design your own nanobots that will help us to survive venturing out into space.

a. Research and report on examples of current research into humans and space travel.
b. Use the internet and your research to identify three questions that could be investigated further.
c. Write your own science fiction story that is packed with challenges, new technologies and excitement.

9.6.4 Life on Mars

The conditions on Mars are very harsh, offering researchers many challenges for making it safe to travel and live there. Mars lacks an ozone layer, the layer that protects inhabitants from lethal doses of solar ultraviolet radiation. No-one knows how much radiation a person living on Mars would be exposed to, but the types of radiation found in space are different from the one found on Earth and much more damaging.

The effects of radiation on the human body are well known. People exposed to high levels of radiation are more at risk of cancer and of having impaired central nervous systems. Damage to the central nervous sytem affects cognitive and motor functioning, which potentially could alter the way people behave.

Increased levels of radiation is very taxing on the human body, resulting in vomiting, fatigue and anaemia, along with increased incidences of heart disease, cataracts and circulatory disease. Radiation exposure also can affect the skin, leading to reddening, ulceration and peeling, as shown in figure 9.57.

NASA is currently investigating unique ways to study the body's response to radiation, finding appropriate countermeasures to protect future travellers to space.

Another risk factor in going to Mars is the isolation people will feel during the journey and once they arrive. Isolation negatively affects mood, cognition, morale and interpersonal skills. It is expected that any journey to space will be mentally demanding, because astronauts usually experience varying degrees of workload and boredom. The lack of fresh food and variety can also be difficult to tolerate not only mentally but also physically, as a result of nutritional deprivation. Another issue that plagues potential human life on Mars is soil toxicity due to high levels of perchlorate. The levels detected on Martian soil are at 0.5 per cent, which though low is toxic to humans.

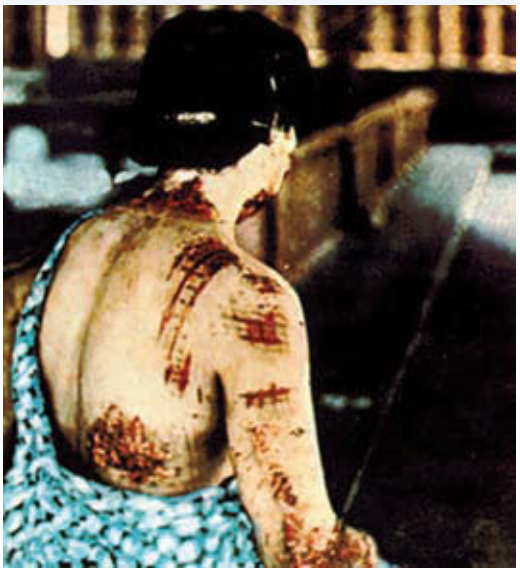

FIGURE 9.57 Acute radiation poisoning can lead to damage to the skin

ACTIVITY: Organisations researching Mars travel

Find out about organisations that are focused on research about travel to and colonisation of Mars. Report your findings in a 'Mars Mania' field guide brochure, PowerPoint presentation, web page or creative story.

9.6.5 Challenges of space exploration

To make Mars more habitable, the entire planet must be terraformed. **Terraforming** involves modifying the environment to make it habitable for Earth-like organisms. The issues that make Mars difficult for life to survive need to be addressed. According to scientists, Mars exists on the outer edge of the habitable zone, a region of the Solar System where liquid water found on the surface of a planet, combined with the correct concentration of greenhouse gases, can increase its atmospheric pressure.

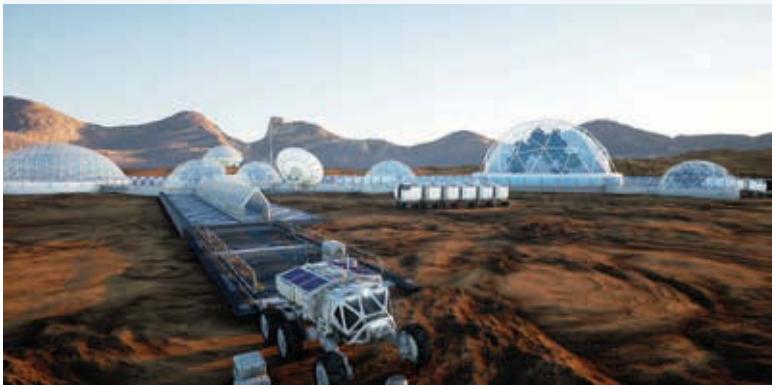

FIGURE 9.58 What might a Mars base colony look like?

In an earlier time during its development, Mars had atmosphere as thick as Earth's, though it is thought that the Sun's solar flares blew it away into space. Artificial global warming would unlock the frozen carbon dioxide on the surface of Mars, helping create the required atmosphere. This sort of global warming would also unleash the frozen water found deep within the planet to create an ocean as deep as 11 metres.

terraforming the modification of an environment, including its atmosphere and temperature, to make a location habitable for Earth-like organisms

If we ever did explore space, we would need to consider various factors.

- Should we be altering our DNA by introducing genes that may give us an increased chance of survival in the different environmental conditions that we are likely to encounter on other planets such as Mars?
- Should we be genetically engineering specific organisms to take with us? If so, what features should they possess?
- Should be cloning ourselves or making replacement parts just in case something goes wrong?
- Should we be developing new technologies that will help keep us alive in environments that we have not evolved to exist in?
- Should we develop our applications of nanotechnology to defend us against alien disease? If we haven't evolved with these alien pathogens, will they be able to infect us? What will their biology be?
- If alien pathogens do invade us, perhaps we could use nanobots or artificial defences. Designs of these types of defence systems have already been suggested; should we develop these ideas further?

DISCUSSION

Select one of the questions from the preceding list. Discuss this question with those around you. Outline your thoughts on this and those of your group, and present your ideas to others in the class.

In the 2015 sci-fi movie *The Martian*, an astronaut is trapped on Mars in the year 2035. With limited food and water available, he improvises, eventually making a garden fertilised with biowaste and purifying water from leftover fuel. Our survival may depend on the applications of old and new technologies to supply requirements essential for life. Some of these technologies may involve the conversion of human wastes into essential nutrients.

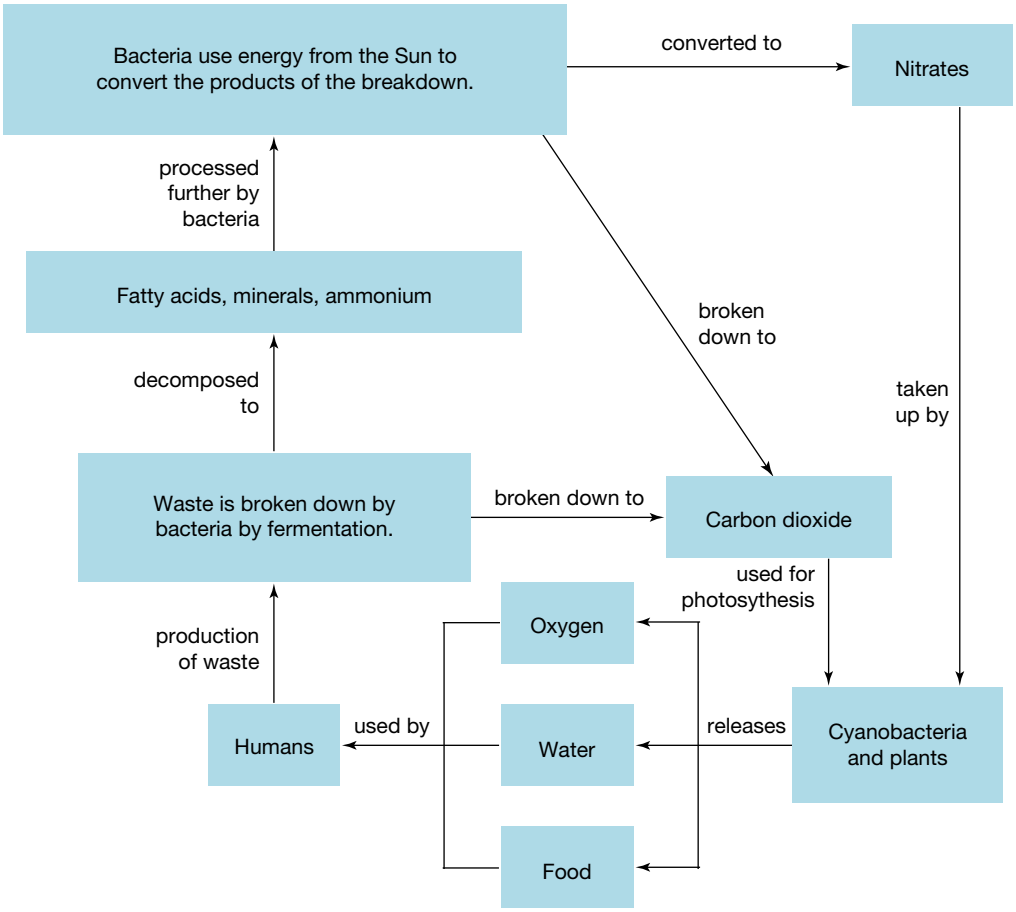

FIGURE 9.59 Human wastes may be used to create food through various conversions.

elog-0623

INVESTIGATION 9.4

Building a cardboard prototype for life on Mars

Aim

To build a cardboard prototype of any piece of equipment or item that humans will need to deal with the harsh conditions found on Mars

Materials

- cardboard
- any other material to make your model

Method

1. Plan a piece of equipment or item for life on Mars. For example:
   - You might focus on the journey to Mars. You could plan a futuristic space elevator, space shuttle or an item for in the shuttle to make the long trip to Mars more comfortable and worthwhile for the travellers occupying it.
   - You might focus on comforts that improve the quality of life. This might be a piece of exercise equipment, a better quality bed, improved showers or toilets on board, or any other object travellers might use.
   - You might focus on making life on Mars more habitable. You could design a smart green house that would be able to grow a variety of crops or a living hub that makes it safe for humans to live inside. You might even like to create a special biosphere or artificial structure enclosing a self-containing ecosystem. This structure and ecosystem will need to be able to support human life. You will need to consider important issues such as heating and cooling, the carbon and oxygen cycle, and potential water production.
2. Research features that your design would need. You might have to do some research into your options or even on new materials that may make your object lighter, stronger and better able to withstand the pressures of travel or life on Mars.
3. Start sketching a prototype for your model and what features it will require.
4. Create a cardboard model of your prototype.

Results

Draw a clear sketch of your model, outlining any features.

Discussion

1. Explain the types of materials you might use in the construction of your prototype, keeping in mind some of the major constraints of your new environment such as availability of raw materials on Mars, and limited access to energy and trees.
2. How would your design help with life on Earth?
3. Imagine you are pitching your design to NASA to get funding. Write a 200-word pitch about why they need to purchase your product.
4. Suggest improvements that could be made to your design.
5. Determine any limitations that exist in making your prototype. Explain these.

Conclusion

Summarise the design of your equipment or item, outlining why it is needed for life on Mars.

on Resources

eWorkbook	Moving to Mars (ewbk-4595)
Video eLesson	Curiosity — a year of discovery (eles-2752)
Weblinks	Space station science
	Mars 2020 mission overview
assesson	Additional automatically marked question sets

9.6 Exercise

learnon

To answer questions online and to receive **immediate feedback** and **sample responses** for every question, go to your learnON title at www.jacplus.com.au.

Select your pathway

LEVEL 1	LEVEL 2	LEVEL 3
Questions	Questions	Questions
1, 2	3, 6	4, 5

Remember and understand

1. Describe what sorts of projects and research are aerospace engineers involved in.
2. Describe the process of terraforming and explain why this is important.

Apply and analyse

3. a. If you found a self-replicating organism living within your computer, what would you do? Discuss your response.
   b. Explain what defines life.
   c. If you were to travel to another planet, what protocols would you have with regards to how you were to treat any life you encountered on that planet?
4. Research and write a two-paragraph summary on the following.
   a. The NASA Haughton–Mars Project (HMP)
   b. The Micro-Ecological Life Support System Alternative (MELiSSA)
   c. NASA research on the feasibility of living in space
   d. Research and development of artificial life

Evaluate and create

5. The first inhabited outpost on Mars will possibly depend on microbes for its essential functions. The MELiSSA option may use microorganisms to convert crew waste into resources that can be recycled. Research this system and use the information to design your own system to support human life on Mars.
6. a. Research the differences between current conventional spacesuits and possible future spacesuits.
   b. Research the possible effects of the Martian atmosphere on the human body.
   c. Suggest spacesuit modifications on the basis of your findings. What sorts of science technologies need to be developed to allow this?
   d. Use your findings to design, sketch and label your future Martian spacesuit.

Fully worked solutions and sample responses are available on your digital formats.

9.7 The science quest continues

LEARNING INTENTION

At the end of this subtopic you will be able to explain how the history of science is linked to the emergence of new discoveries.

9.7.1 The quest continues

Why bother asking questions about the world around you? Why not just accept the way things are? What makes scientists do what they do? Do we really need science?

Science does not occur in a vacuum. Science is about people and their quest to find out about the hows, whys and wheres of the world around them. Science employs as its most important tools imagination, insight and the desire to understand or find out for the individual or for others. Some discoveries have been made accidentally, others after sequential and thorough use of scientific methods and procedures. The societies in which scientists live greatly influence the science in which they become involved.

9.7.2 Looking to the future

Can we fight alien diseases?

Should we develop our applications of nanotechnology to defend us against alien disease? If we haven't evolved with these alien pathogens, will they be able to infect us? What will their biology be?

If they do invade us, perhaps we could use nanobots or artificial defences. Designs of these types of defence systems have already been put forward; should we develop these ideas further?

Plastic antibodies

Antibodies made entirely from plastic have already been used to save the lives of mice injected with bee venom. These artificial antibodies contain cavities moulded to match the shapes of their target molecules. In the future, these could be used in humans to combat toxins or even to protect against proteins that cause allergic reactions to pollen and some foods.

These plastic antibodies were made by a process called **molecular imprinting** — a process similar to making a plaster cast of your hand but at a nanoscale. The process involves taking a plastic cast of the target molecule (such as a toxin) by mixing it with monomers (small molecules) that mould themselves around it. When the original target molecule is dissolved, these casts have the specific shape for trapping the target molecule.

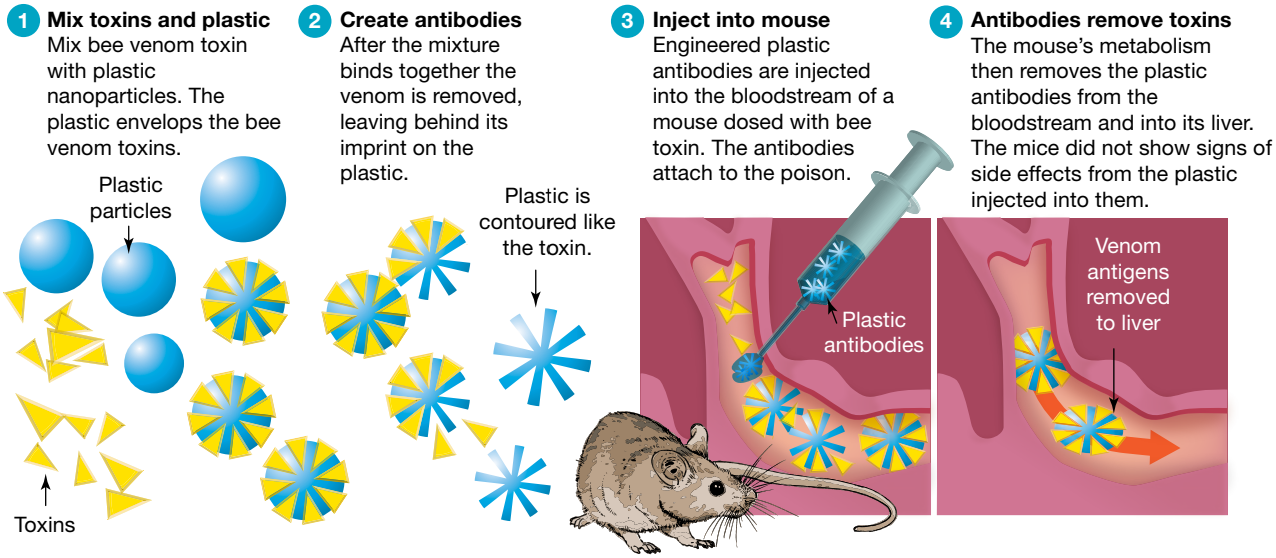

FIGURE 9.60 How do plastic antibodies work?

The process of how plastic antibodies are used is shown in figure 9.60. It is anticipated that after these plastic antibodies have been injected into the body and have captured their target molecule (the venom or toxin), they would be engulfed by white blood cells and removed from the bloodstream to be destroyed by the liver. If these artificial antibodies are made of biodegradable materials, their destruction will be less risky.

molecular imprinting a process by which molecules that match a target molecule can be made

Who are you and where are you going?

Do we need to develop a separate set of ethics to live by while we travel in space and when we get to our destination? If so, what should they be? Are you interested in going on a journey that will take you further from Earth than anyone has been before? The future may looks very different based on the technologies we have and the journeys we go on.

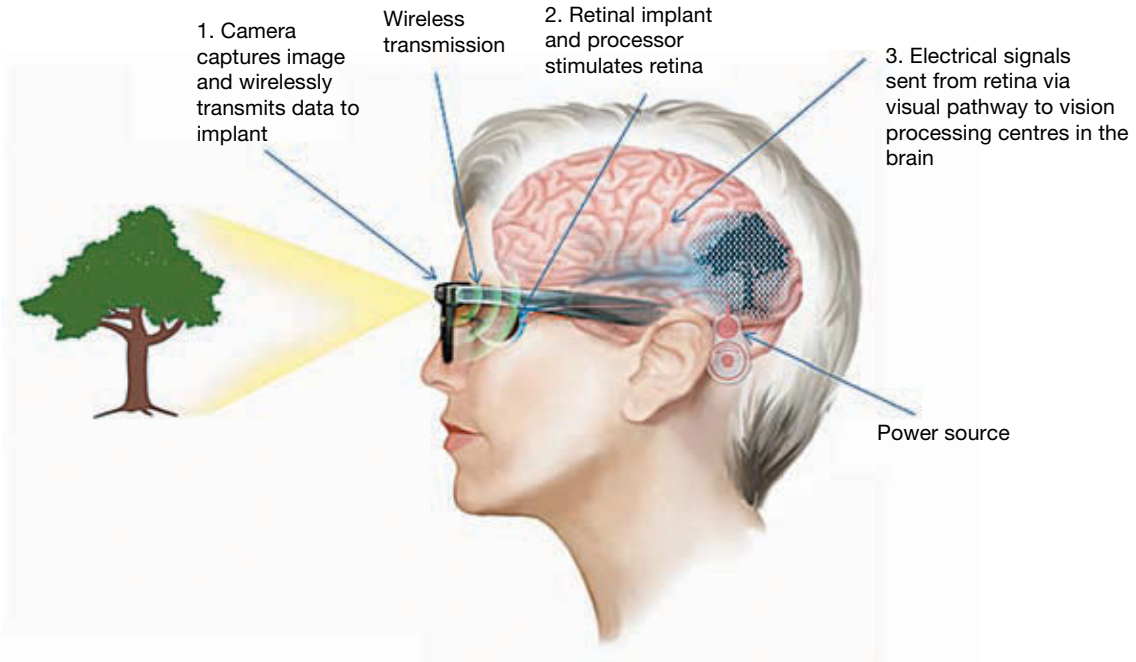

FIGURE 9.61 What might the future look like seen through bionic eyes?

Source: Image courtesy of Bionic Vision Australia.

9.7.3 Science quests throughout history

TABLE 9.3 Science quests through history

Year	Scientific events	Other events
1784	Benjamin Franklin invents bifocals.	Life expectancy is about 35.5 years.
1829	Stephenson's *Rocket* launches the start of the railway age.	Jean-Baptiste de Larmack dies and Jules Verne turns one.
1831	Faraday discovers electromagnetic induction.	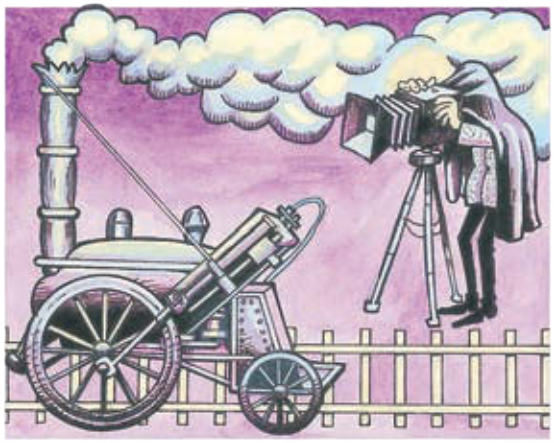
1833	Gauss's electric telegraph key is invented. Anselme Payen isolates the first enzyme — diastase.	
1834	Lindsay achieves continuous electric light.	
1837	Photography is invented.	
1838	Matthias Schleiden suggests that all plants are made up of cells.	
1842	Ether anaesthesia is invented.	
1845	Parson's giant telescope begins a new era of astronomy.	
1846	Guncotton, the first modern explosive, is invented.	
1848		The Year of Revolutions: Second Republic in France
1852	Vulcanite (hard rubber) is created.	Third Empire begins under Louis Napoleon.
1853	The internal combustion gas engine is invented.	
1854	Chemically produced aluminium is created.	
1855	Ruhmkorff's bichromate battery is created.	
1857	Singer's domestic sewing machine is invented. The first electric street lighting is installed in Lyon.	
1858	Rudolf Virchow suggests that cells can only arise from pre-existing cells.	
1859	Darwin's *On the Origin of Species* is published.	Gregor Mendel turns 37 and Charles Darwin turns 50.
1863	Huxley's *Man's Place in Nature* is published and TNT is invented.	Jules Verne's *Five Weeks in a Balloon* is first published.
1864	Nobel introduces nitroglycerine and Pasteur introduces pasteurisation.	Jules Verne's *A Journey to the Centre of the Earth* is first published.
1865	Aerophore, a compressed-air diving apparatus, is invented by Rouquayrol and Denayrouze. Gregor Mendel discovers patterns of inherited characteristics.	Jules Verne's *From the Earth to the Moon* is first published.
1868	Leclanché invents a dry-cell non-rechargeable battery.	
1869	Celluloid is discovered. Dmitri Mendeleev proposes the periodic table.	Marie Curie turns two and H. G. Wells turns three.
1870	Chewing gum and the washout toilet are introduced.	Jules Verne's *Twenty Thousand Leagues Under the Sea* is published.
1873	Remington introduces the mass-produced typewriter.	Jules Verne's *Around the World in 80 Days* is published.

TABLE 9.3 Science quests through history (*continued*)

Year	Scientific events	Other events
1876–1878	Thomas Edison makes his first talking machine — the phonograph.	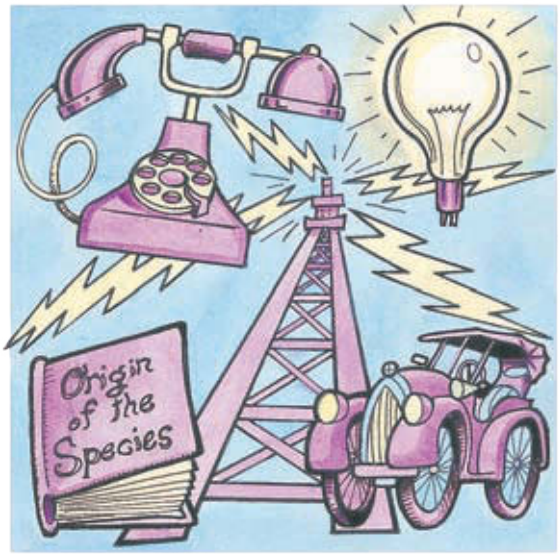
1878	The cathode-ray tube (later the basis for television) is invented and Alexander Graham Bell invents the telephone.	
1879	Swan makes the first practical electric light bulbs in London and Edison makes them in the USA.	
1885	Daimler and Benz work on the first motorcar with an internal combustion engine.	
1887	Hertz discovers electromagnetic waves (the basis for radio).	
1889	Data-processing computer using punched cards is invented.	
1892	Ivanovsky discovers the virus. Diesel engine is invented.	
1893	The solar-electric cell is invented. The first open-heart surgery is performed.	
1894	Guglielmo Marconi's wireless telegraphy is invented.	Aldous Huxley is born.
1895	Röntgen discovers X-rays.	H. G. Wells's *The Time Machine* is published.
1896	Cavendish discovers electrons.	
1898	Krypton and neon are discovered. Holland's submarine is invented. Curie discovers the two radioactive elements radium and polonium.	H. G. Wells's *The War of the Worlds* is published. Albert Einstein turns 19, Alexander Fleming turns 17 and Howard Florey is born.
1899	Electric wave wireless telephone and the wire tape-recorder are invented.	H. G. Wells's *The First Men in the Moon* is published. The Boer War begins.
1900	Planck's quantum theory is proposed. Von Zeppelin's dirigible airship is invented.	Life expectancy is about 45 years.
1901	The first signals are sent across the Atlantic Ocean and received. The first electric hearing aid is invented. Wilhelm Röntgen's discovery of X-rays wins him one of the first Nobel Prizes.	Australia becomes a federation.
1902	The ionosphere is discovered by Kennelly-Heaviside and hormones are discovered by Bayliss and Starling.	
1903	The Wright brothers fly in their first successful 'heavier than air' machine.	
1905	Einstein's *Special Theory of Relativity* is published and the first artificial joint is used in an arthritic patient's hip.	Jules Verne dies.
1911	Ernest Rutherford ('father of nuclear energy') proposes a model for the atom.	Aldous Huxley has his 17th birthday.
1914		World War I begins.

(*continued*)

TABLE 9.3 Science quests through history (*continued*)

Year	Scientific events	Other events
1927	George Lemaître theorises that the universe has been expanding from a 'primal atom'. His theory is later popularised as the 'big bang'.	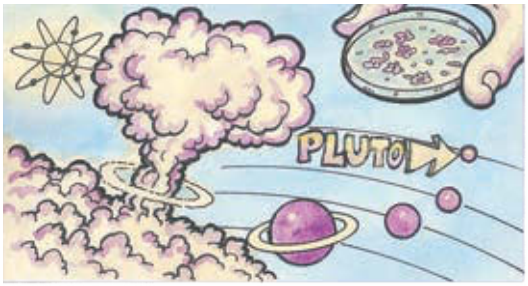
1928	Penicillin is accidentally discovered by Alexander Fleming.	
1929	Electroencephalogram is first introduced and Hubble's Law, a strong pillar of the Big Bang theory, is discovered.	
1930	Pluto is discovered.	
1931		Aldous Huxley's *Brave New World* is first published.
1933	The first electron microscope is built.	
1936	The first artificial heart is invented.	James Watson turns 4, Rosalind Franklin and Isaac Asimov turn 16, Francis Crick turns 20.
1939		World War II starts.
1943	Barbara McClintock suggests the existence of 'jumping genes' in her studies on maize.	
1944	Pfizer is the first to mass-produce penicillin.	Infant deaths steadily decline.
1945	Kidney dialysis machine is first used and the first atomic bomb is detonated during a secret test in Alamagordo, New Mexico.	World War II ends.
1947	The sound barrier is broken. The supersonic age begins.	
1949		George Orwell's *Nineteen Eighty-Four* is first published.
1953	Watson and Crick decipher the structure of DNA.	
1957	*Sputnik* is launched.	
1963		Robert A. Heinlein's *Time for the Stars* is first published. John F. Kennedy is assassinated.
1965		Frank Herbert's *Dune* is first published.
1969	'One small step for a man, one giant leap for mankind' — Neil Armstrong is the first man to walk on the Moon.	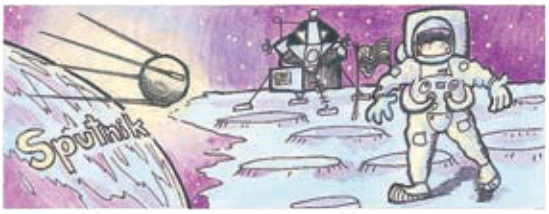
1971	Nuclear magnetic resonance imaging is used to diagnose illnesses. Black holes are discovered by sensors of the *Explorer 42* spacecraft in the Cygnus constellation.	
1972	The first global views of Mars are returned by *Mariner 9*.	
1976	Genentech company is formed by the venture capitalist Swanson and the biochemist Boyer to exploit Boyer's gene-splicing techniques. The *Viking 1* makes the first landing on Mars.	Isaac Asimov's *The Bicentennial Man* is published.
1977		George Lucas's *Star Wars* is released.
1980		Life expectancy is about 75 years.
1982	Sally Ride is the first US woman in space.	Robert A. Heinlein's *Friday* is first published. Anne McCaffrey's *The Crystal Singer* is published (written 1974–1975).

TABLE 9.3 Science quests through history (*continued*)

Year	Scientific events	Other events
1983	Barbara McClintock wins the Nobel Prize for Medicine for her discovery of 'jumping genes'.	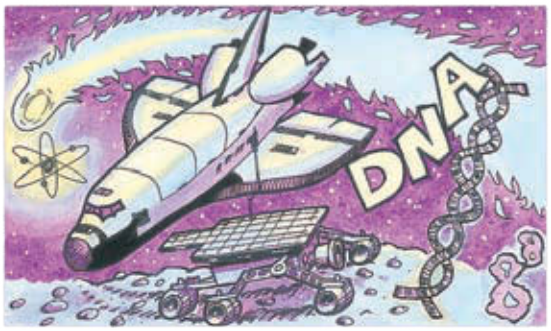
1984	Meteorite ALH-84000 is discovered in Antarctica.	
1988	The National Institutes of Health and the Department of Energy embark on the International Human Genome Project.	
1989	Physicist Stephen Hawking's *A Brief History of Time* is published.	
1990	Gene therapy is first attempted on a human.	Retirees outnumber teenagers for the first time in history.
1995	The first electronic atlas of the human body is created — the visible man whose frozen cadaver was sliced into one-millimetre increments.	
1996	The first complete genome of a life form, a yeast, is sequenced. US scientists reveal that meteorite ALH-84000 is Martian and contains organic compounds and microfossils.	
1997	The cloning of Dolly the sheep is revealed.	
1998	Evidence of planets orbiting stars in other galaxies is found.	
1999	Simple organic molecules discovered in outer space, leading to new hypothesis about extraterrestrial life.	Human chromosome 22 is sequenced.
2000	Australia's first cloned animal is born — Suzi the calf. Scientists at Monash University are involved in developing a method of growing body parts from embryonic stem cells.	Olympic Games are held in Sydney. Human chromosome 21 is sequenced.
2001		'9/11': Hijacked planes crash into the World Trade Center in New York.
2003	The Human Genome Project completed. More than 20 000 human genes mapped.	Australia's population reaches 20 million.
2004	The remains of an 18 000 year old, one-metre tall hominin skeleton found on the Indonesian island of Flores is formally named *Homo floresiensis* and nicknamed the 'hobbit'.	
2006	A paralysed man has a brain implant that allows him to control a computer using the power of thought. The definition of a planet is changed and Pluto is now considered a dwarf planet. A genetic study suggests that human and chimp ancestors may have interbred long after their lineages had split.	Commonwealth Games are held in Melbourne. Steve Irwin (known as the Crocodile Hunter) dies after being stung by a stingray while filming a marine documentary.
2008	The first direct observations of exoplanets are made. Ice is discovered on Mars.	US president Barack Obama is elected.
2010	The first self-replicating synthetic bacterial cell is created.	

ACTIVITY: Continuing the timeline

Add other scientific quests, events or Australian Nobel Prize winners to the science quests timeline in table 9.3, taking it from 2010 to current times.

on Resources

eWorkbook	Great ideas and lucky breaks (ewbk-5068)
assesson	Additional automatically marked question sets

9.7 Exercise

learnon

To answer questions online and to receive **immediate feedback** and **sample responses** for every question, go to your learnON title at www.jacplus.com.au.

Select your pathway

LEVEL 1	LEVEL 2	LEVEL 3
Questions	Questions	Questions
1, 4	2, 3, 7	5, 6, 8

Remember and understand

1. Describe and provide examples of molecular imprinting.
2. Outline how plastic antibodies are created.

Apply and analyse

3. a. Select a year (or time period) and find out as many different scientific discoveries as you can that emerged during that time period.
   b. Suggest implications of the scientific discoveries or events on the people of that time and on people in future times.
4. Find out about the winners of scientific Nobel Prizes and their work. Summarise your findings on this. What did they discover and why was their work deemed worthy of such a prestigious award?
5. Explain one area of our lives that could be improved by science. Be specific in discussing what is currently wrong with this area and how science could improve it. Consider sociological, economic, political or cultural factors that could be affected as a result of this improvement.
6. Describe two applications or ways that science has had a positive impact, has helped humanity by making our lives easier or has been a useful addition to what we had before its invention. Discuss how we coped before this application was introduced and how our lives have changed since it came into being.

Evaluate and create

7. Can you think of some immediate or future problems that can be solved by science? Propose a way that science might help with this.
8. Between 1980 and 1999, the Repository for Germinal Choice (dubbed the 'Nobel Prize sperm bank') was operational in California, USA. Its main goal was to house the sperm of geniuses from around the world, the DNA of which would be used to impregnate many females all at once with the DNA of intelligent and genius men. Find out about this sperm bank and discuss the ethics associated with this sort of business.

Fully worked solutions and sample responses are available on your digital formats.

9.8 Review

Access your topic review eWorkbooks

Topic review Level 1	Topic review Level 2	Topic review Level 3
ewbk-5077	ewbk-5079	ewbk-5081

on Resources

9.8.1 Summary

Endless possibilities

- Science fiction seems to be merging with science so that many of the effective devices we see on the big screen predict new and emerging technologies of the future. Similarly, some of the issues seen in movies such as *Contagion* parallel real life, teaching people how to respond in international emergencies.
- Artificial intelligence (AI) is the technology involved in mimicking human abilities while machine learning trains machines to learn new skills. While many in the western world fear the development of artificial intelligence and robots, we are quickly warming up to them and realising the usefulness they have for improving how we do things.
- Genetically modified food products means food is becoming more nutritious, crops can be grown nearly everywhere and will be able to defend themselves against a host of pesticides.

From superheroes to super science

- As in current sci-fi films, carrying mutant genes or genetically modifying humans by changing human characteristics could prove to be beneficial in future projects such as the colonisation of Mars.
- The solution to many design challenges can be found in nature in a process known as biomimicry.

The nanoworld

- Nanomaterials such as carbon nanotubes (CNTs) and nanowires are being used to create nanorobots and nanospiders with highly sensitive nanobiosensors. These new super-powerful devices will change the way we receive medical treatments and improve conditions affecting every part of our body by delivering targeted potent medications to specific target sites and through robot controlled surgeries that will be able to operate on the most fragile areas of the human body.

Stem cells

- Stem cells, regardless of their source, and stem cell therapy will be the secret to transforming us from humble human beings into super-humans who will be able to grown new limbs, self-repair and replace organs that are no longer functioning.
- The technology and scientific know-how already exists in using stem cells to create laboratory-made human organoids such as minibrains that are genetically similar in structure and function to the brain of a five-month-old human fetus. This is transforming the way diseases are studied and treated.

Moving to Mars

- Colonising Mars is quickly becoming a reality. NASA is currently looking at ways to transform Mars to make it more hospitable to humans in a process known as terraforming.
- Mars is currently being explored remotely through the use of specialised robotic vehicles called rovers. They are currently on Mars looking for evidence of life, collecting myriad data and images, digging into the Martian surface, studying its topography, collecting rock and mineral samples and analysing the current conditions on Mars.
- NASA is investigating the adverse effects that space travel and being in space long term can have on living organisms. Science experiments are currently underway to find ways to grow crops in space and to help humans adapt to withstand the rigours of space travel.

9.8.2 Key terms

abiotic factors the non-living things in an ecosystem
artificial intelligence technologies that are able to perform tasks that usually require human intelligence
asexual reproduction reproduction that does not involve fusion of sex cells (gametes)
biomimicry the practice of developing new products and technologies based on replicating or imitating design in nature
biosilification the ability to manipulate silicon at the nanoscale that involves the use of living cells
cosmetology the study and application of beauty treatment
cryotherapy a form of cold therapy which exposes the body to extremely low temperatures for up to three minutes to promote healing at the cellular level
cybernetics the science of communications and automatic control systems in both machines and living things
dendrimer branched molecules that make up certain nanoparticles
diatoms tiny, single-celled algae
endogenous stem cells adult stem cells that are tissue-specific
gene therapy technique that uses the modification of genes to treat or prevent disease
gene segment of a DNA molecule with a coded set of instructions in its base sequence for a specific protein product; when expressed, may determine the characteristics of an organism
genetically modified organism any organism that has had their genome altered in some way
hypoxic a condition in which oxygen levels are reduced
lotus effect the repellence of water on the surface of lotus leaves; also known as superhydrophobicity
molecular imprinting a process by which molecules that match a target molecule can be made
multipotent stem cells stem cells that can give rise to only certain cell types
mutated gene the gene with an altered genetic sequence
nanobots miniscule sized robots on a nanoscale that can be used in medicine
nanometer one billionth of a metre
nanotechnology a rapidly developing field that includes studying and investigating our environment at a molecular level (on the nanoscale) and then applying what we learn to a variety of technologies
nanotubes cylindrical molecules usually made of a single layer of carbon atoms
nanowires extremely thin wires on the nanoscale
pandemic a widespread outbreak of a disease that affects multiple countries in different regions globally
phenotype the characteristics of an organism that result from the expression of genes, which may also be influenced by the environment
platelet rich plasma blood plasma which is rich in a patient's own platelets that can be used to treat injuries and in cosmetology
pluripotent stem cells stem cells that can give rise to most cell types
silica a hard colourless mineral; also known as silicon dioxide
somatic cell any cell of the body except sperm and egg cells
stem cells special cells that are able to develop into many different cell types
terraforming the modification of an environment, including its atmosphere and temperature, to make a location habitable for Earth-like organisms
totipotent stem cells the most powerful stem cells that can rise to all cell types
transgenic organism an organism with genetic information from another species in its genome
Van der Waals forces very weak molecular interactions
vasoconstriction narrowing or constriction of the blood vessels
xenotransfusion a process in which other animals are used for blood transfusions for humans
xenotransplant a process in which organs for transplantation are taken from animals other than humans

on Resources

Digital document	Key terms glossary (doc-34966)
eWorkbooks	Study checklist (ewbk-5083) Literacy builder (ewbk-5084) Crossword (ewbk-5086) Word search (ewbk-5088)
Practical investigation eLogbook	Topic 9 Practical investigation eLogbook (elog-0816)

9.8 Exercise

learnON

To answer questions online and to receive **immediate feedback** and **sample responses** for every question, go to your learnON title at www.jacplus.com.au.

Select your pathway

LEVEL 1	LEVEL 2	LEVEL 3
Questions	Questions	Questions
1, 3, 4	2, 5, 8	6, 7, 9, 10

Remember and understand

1. Describe artificial intelligence and provide two examples.
2. Outline the similarities and differences between the following.
   a. Embryonic and adult stem cells
   b. Nanotubes and nanowires
   c. Genetically modified and transgenic
3. Discuss and explain three risks that rovers could face while being on Mars.

Apply and analyse

4. a. Describe the issues faced by NASA in colonising Mars. For each issue, list a way to solve that problem referring to the concept of terraforming the planet.
   b. In the table, list two problems any human traveller would encounter in their journey or life on Mars. For each issue explain the reason for this experience and a potential solution to the problem.

TABLE Problems related to Mars

Problem	Cause	Solution
1.		
2.		

5. Mars and Earth share a number of similarities. After doing some research and comparing the two planets, answer the following questions.
   a. List two ways that Earth and Mars are *similar*. Provide one reason each of these similarities exists.
   b. List two ways Earth and Mars are *different*. Provide one account for why each of these differences exists.
   c. Rovers are a type of robot. Explain two features that rovers must have in order to have a long life travelling the planet and exploring it.
   d. Discuss two advantages of using robots to explore Mars versus sending a human mission to do the same task.

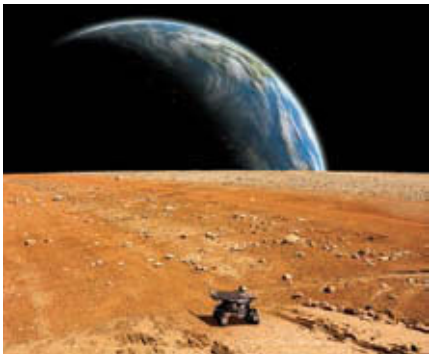

6.

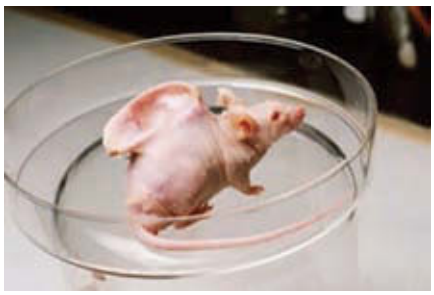

Recently a structure resembling a human ear was shown to be growing on the back of a Vacanti mouse (another name for a laboratory mouse). Explain how this phenomenon came to be. Your answer should explain what the object was that was growing on the mouse's back, how it got there, what samples were used to create it, how it took its shape and the reason this mouse was used.

7. Discuss three terraforming techniques that can be used to address several of the issues stopping NASA from sending astronauts to Mars. Explain each technique as thoroughly as possible. Use diagrams to help you explain the concept and technology used.

Evaluate and create

8. Biosensors are currently used in the food industry to measure carbohydrates, alcohols and acids and so check the quality of the food being produced. These devices can also be used to check fermentation when making certain foods such as beer, yoghurt and soft drinks.
   a. Describe what a biosensor could measure when used in this way.
   b. Biomedical sensors with high sensitivity could make it possible to detect diseases in their early stages and are the future of biomedical sciences. List two uses that these sorts of sensors might have.
   c. Explain what the term *nanosensors* means.
   d. Describe how nanowires and nanotubes improve the functionality of a biosensor. Justify your response.
9.

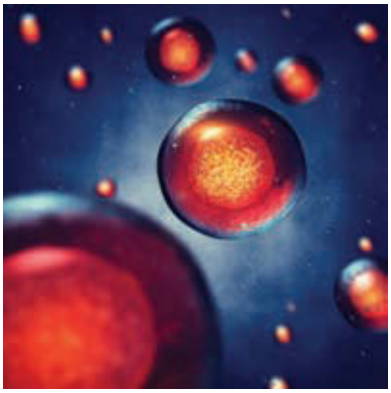

Select a disease such as paralysis, diabetes, cirrhosis of the liver or any other serious illness you would like to see cured and outline the following.
   - How stem cells could be used to eradicate the illness
   - How the cells would be sourced and matured
   - The process of specialisation needed
   - How stem cells would be injected into the site
   - How the treatment would unfold for the patient and what outcomes they would expect to see

10. a. Somatic gene therapy is not yet a reality. It is currently in its experimental phase but promises to either treat or prevent serious illnesses such as cancer, cystic fibrosis and even heart disease. Explain what the treatment is and how it would work.
    Your response should consider the following.
    - The definition of a somatic cell
    - Where the genes to cure a given illness would come from
    - How the genes would be inserted
    - Where they would be introduced into the body
    - The name of one biotechnology company that is currently engaging in this line of work
    - One project this company is currently working on
    - How this research could benefit the lives of the recipients of this particular therapy

    b. Gene therapy does not come without risk. Discuss one of the major complications that could emerge from the use of this technology and a potential way to solve this problem.

Fully worked solutions and sample responses are available in your digital formats.

on Resources

eWorkbook Reflection (ewbk-3038)

teachon

Test maker

Create customised assessments from our extensive range of questions, including teacher-quarantined questions.
Access the assignments section in learnON to begin creating and assigning assessments to students.

RESOURCE SUMMARY

on Resources

Below is a full list of **rich resources** available online for this topic. These resources are designed to bring ideas to life, to promote deep and lasting learning and to support the different learning needs of each individual.

9.1 Overview

eWorkbooks
- Topic 9 eWorkbook (ewbk-5059)
- Student learning matrix (ewbk-5063)
- Starter activity (ewbk-5061)

Video eLesson
- Nanocoating (eles-4185)

Practical investigation eLogbooks
- Topic 9 Practical investigation eLogbook (elog-0816)
- Investigation 9.1: Life in 2050 (elog-0617)

9.2 Endless possibilities

eWorkbook
- Inventions and innovations (ewbk-5064)

Video eLesson
- Faster computing (eles-1077)

Weblinks
- Is AI humankind's last invention?
- Facts and statistics on transplants in Australia
- Organ donation in the United States

9.3 From superheroes to super science

eWorkbook
- Science under scrutiny (ewbk-5066)

Video eLessons
- Diatoms (eles-2744)
- The lotus effect (eles-2743)
- Velcro (eles-2742)

Practical investigation eLogbook
- Investigation 9.2: Using biomimicry to design a car (elog-0619)

Weblink
- Elon Musk's plans to colonise Mars

9.4 The nanoworld

eWorkbook
- Killer-bot (ewbk-5070)

Video eLessons
- Nanobot (eles-4284)
- Nanofabrication centre (eles-4285)

Practical investigation eLogbook
- Investigation 9.3: Making a spider-bot (elog-0621)

Weblinks
- Nanobots propel through the eye
- The sounds of nanotechnology
- Translating proteins to music
- Making music from proteins
- Vibranium in the real world

9.5 Stem cells

eWorkbook
- The uses of stem cells (ewbk-5072)

Weblinks
- Scientist mass produces minihearts
- Stem cells

9.6 Moving to Mars

eWorkbook
- Moving to Mars (ewbk-4595)

Video eLesson
- Curiosity — a year of discovery (eles-2752)

Practical investigation eLogbook
- Investigation 9.4: Building a cardboard prototype for life on Mars (elog-0623)

Weblinks
- Space station science
- Mars 2020 mission overview

9.7 The science quest continues

eWorkbook
- Great ideas and lucky breaks (ewbk-5068)

9.8 Review

Digital document
- Key terms glossary (doc-34966)

eWorkbooks
- Topic review Level 1 (ewbk-5077)
- Topic review Level 2 (ewbk-5079)
- Topic review Level 3 (ewbk-5081)
- Study checklist (ewbk-5083)
- Literacy builder (ewbk-5084)
- Crossword (ewbk-5086)
- Word search (ewbk-5088)
- Reflection (ewbk-3038)

Practical investigation eLogbook
- Topic 9 Practical investigation eLogbook (elog-0816)

To access these online resources, log on to **www.jacplus.com.au**.

10 Psychology

LEARNING SEQUENCE

online only

10.1 Overview
10.2 Introducing psychology
10.3 The brain
10.4 Intelligence
10.5 Emotions and communication
10.6 Sleep and sleep disorders
10.7 Psychopathology
10.8 Treatment of mental disorders
10.9 Groups and social psychology
10.10 Forensic psychology
10.11 Review

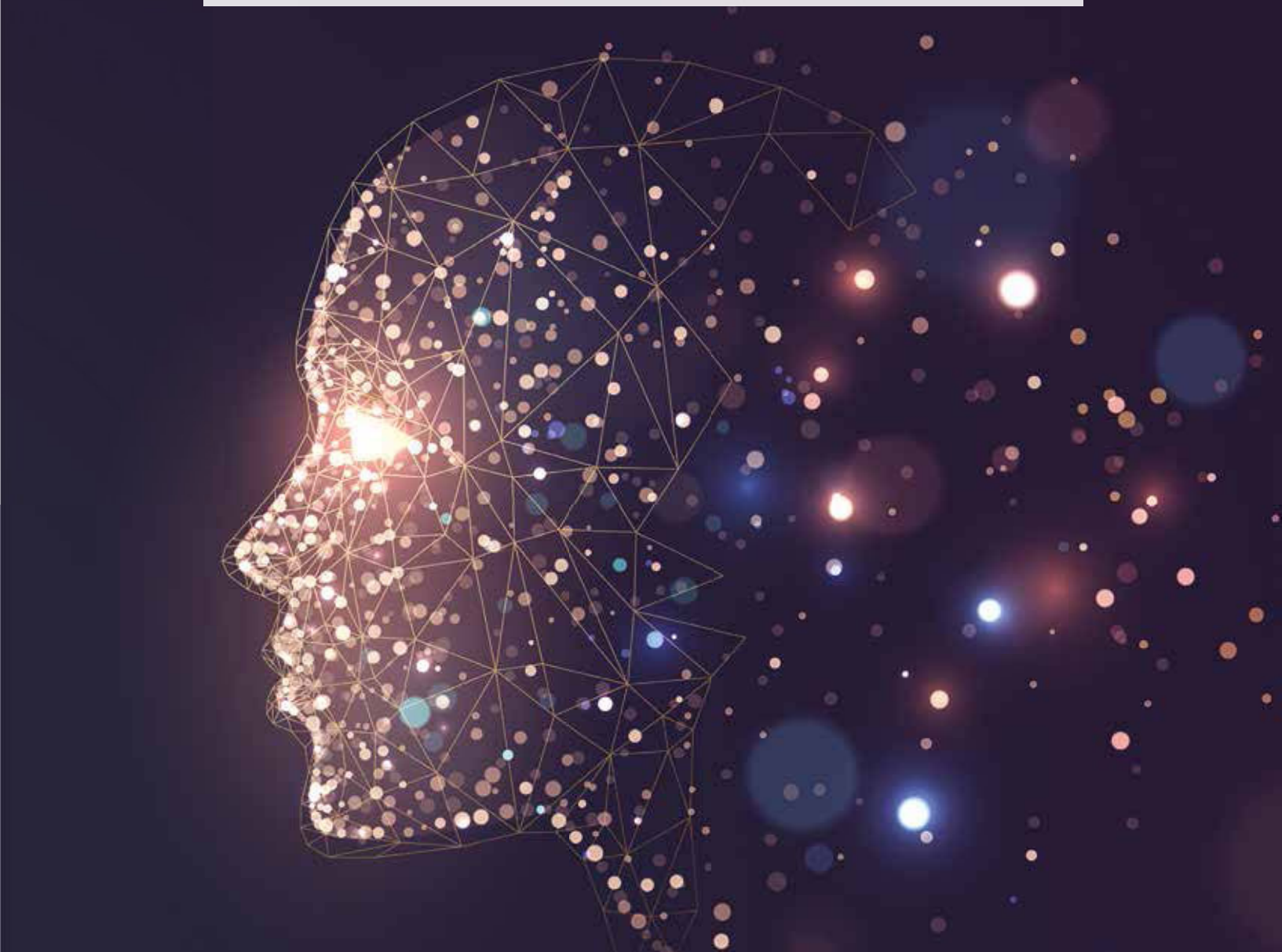

10.1 Overview

Numerous **videos** and **interactivities** are embedded just where you need them, at the point of learning, in your learnON title at www.jacplus.com.au. They will help you to learn the content and concepts covered in this topic.

10.1.1 Introduction

Humans need to react to changes both within and outside their bodies. The brain is the control centre of the human body. It allows us to sense and perceive, interpret and react to our environment — every second of every day. Our brain controls how we think, feel and behave. Without it we would be unable to solve a difficult maths problem, remember our last birthday or sing our favourite song. The branch of science that investigates how our brain influences our thoughts, feelings and behaviours is called psychology. Psychology is a growing science, investigating interesting ideas such as why serial killers kill, why we compete against each other and why stress makes us sick.

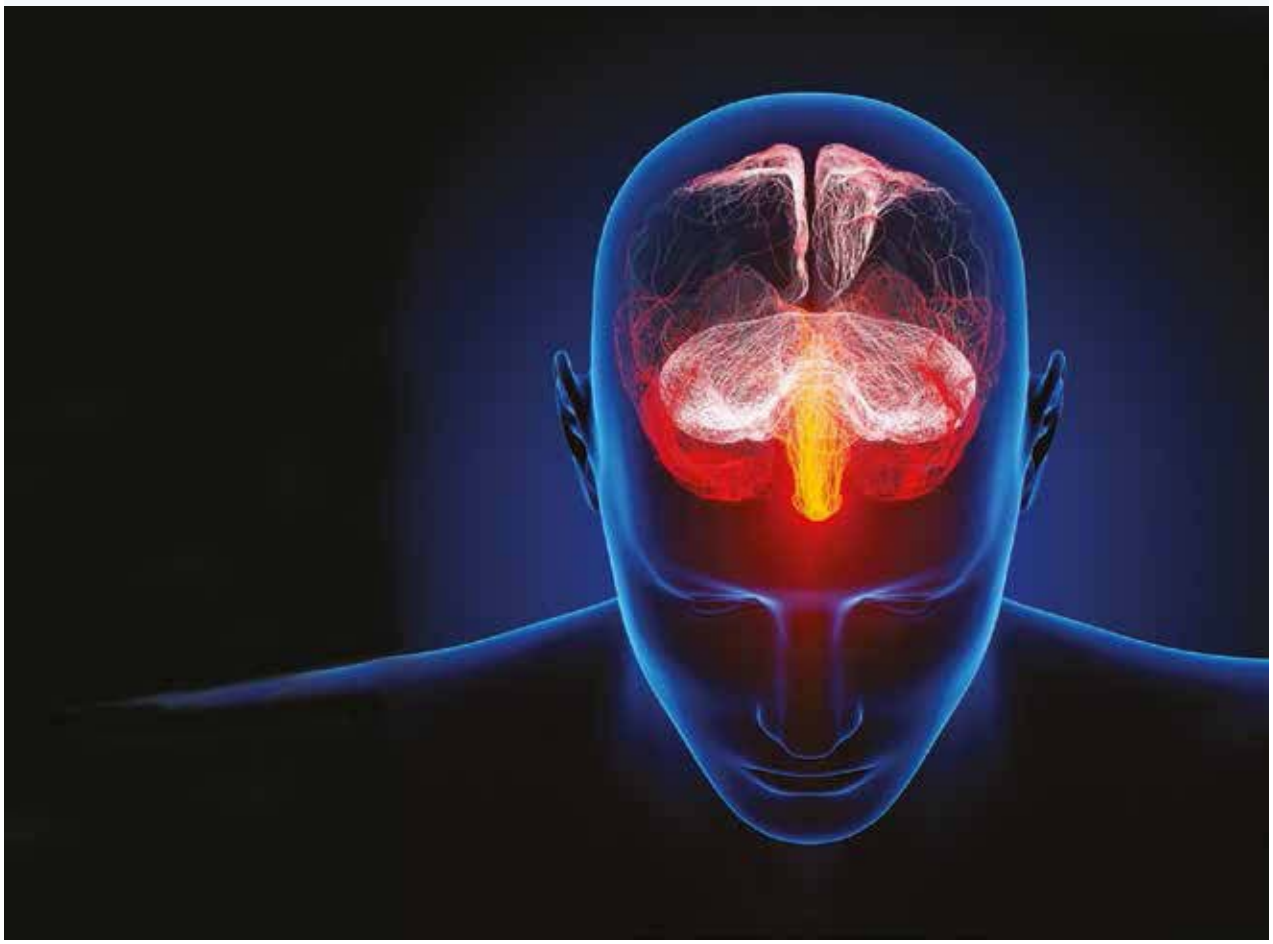

FIGURE 10.1 Psychology is the study of the brain — thoughts, feelings and behaviours.

10.1.2 Think about psychology

1. Without our brain, what would we be able to do? What wouldn't we be able to do?
2. What areas of psychology have you already heard about?
3. Name as many movies or television shows as you can that have depicted someone with a mental disorder.
4. How does the brain control our behaviour?

10.1.3 Science inquiry

Designing experiments in psychology

Like other branches of science, psychology relies on the scientific method for design of experiments. Using the scientific method allows researchers to conduct studies in a consistent, structured manner that allows them to draw appropriate conclusions from the data collected. However, as psychology is the study of human thoughts, feelings and behaviours, the experiments in psychology often rely on human volunteers.

The participants in a research study are referred to as a **sample**. A sample is a group of individuals selected from a larger group that has been chosen to be studied (known as a **population**). A sample is a critical element in psychological research. It should be representative of the population of interest and of sufficient size to ensure that accurate conclusions and generalisations are able to be drawn from the research.

Experimental groups and control groups

In an experiment, participants allocated to the **experimental group** are exposed to the *variable* being tested — known as the *independent variable*. The experimental group is often also referred to as the *treatment group*.

Participants allocated to the **control group** *are not* exposed to the variable being tested (the independent variable). However, they are treated exactly the same way as the experimental group in all other aspects of the experiment. These participants are used as a means of *comparison* with the experimental group.

sample a smaller group of individuals selected from a larger group that has been chosen to be studied

population the entire group of people who are being studied from which a sample is selected

experimental group a group of participants within an experiment who are exposed to the variable being tested

control group a group of participants within an experiment who are not exposed to the variable being tested, and are used to compare to the experimental group

Experiment to test influence of energy drink on performance at the gym

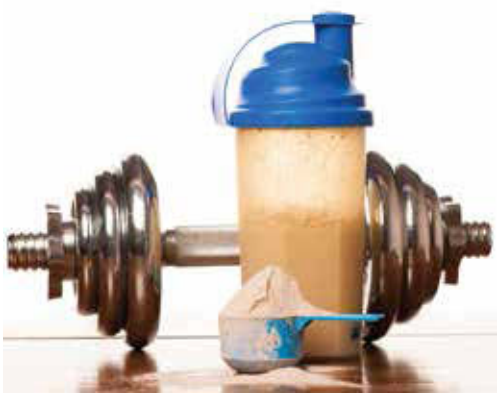

Researchers wanted to test the effects of a new energy drink, *Fast Emu*, on people's energy levels at a gym. Researchers hypothesised that people who drank *Fast Emu* before their fitness session would perform better throughout the session compared to those people who drank water only.

1. Identify the independent variable and the dependant variable for this research topic.
   To minimise participant-related variables (individual differences between people), researchers chose to use a matched-participants design for this experiment, where individuals are 'matched' on personal characteristics, skills or abilities that relate to the research.
2. Suggest a sample group for the experiment. Remember the sample group should be representative of the population of interest and of sufficient size to ensure that accurate conclusions and generalisations are able to be drawn from the research.
3. Suggest a research hypothesis.
4. Suggest an experiment to test the hypothesis, identifying the method for the control group and the experimental group.

on Resources

eWorkbooks Psychology eWorkbook (ewbk-6424)
Student learning matrix (ewbk-6426)
Starter activity (ewbk-6427)

learnon Access and answer an online Pre-test and receive **immediate corrective feedback** and **fully worked solutions** for all questions.

10.2 Introducing psychology

LEARNING INTENTION

At the end of this subtopic you will be able to recognise that psychology is the study of the mind, through thoughts, feelings and behaviours, and be able to provide examples of some different types of psychologists.

10.2.1 Psychology is a science

The term **psychology** originated from two Greek terms — *psyche*, which means mind, and *logos*, which means study or knowledge. Therefore, psychology can be explained as the study of the mind. This definition has broadened over time, and the most currently accepted definition of psychology is *the systematic study of thoughts, feelings and behaviours*.

FIGURE 10.2 Differentiating between thoughts, feelings and behaviours

Thoughts	Feelings	Behaviours
A thought (mental activity or cognition) is like a person inside your head talking to you. A dog walking down the street may make you think 'That dog looks sad. I wonder if he is lost.'	A feeling is the emotion that you have at any one time. Examples of feelings include sadness, anger, and happiness. Another name for feelings is affect.	A behaviour is any observable action. This means anything you do. An example of a behaviour is jumping up and down or patting a dog.

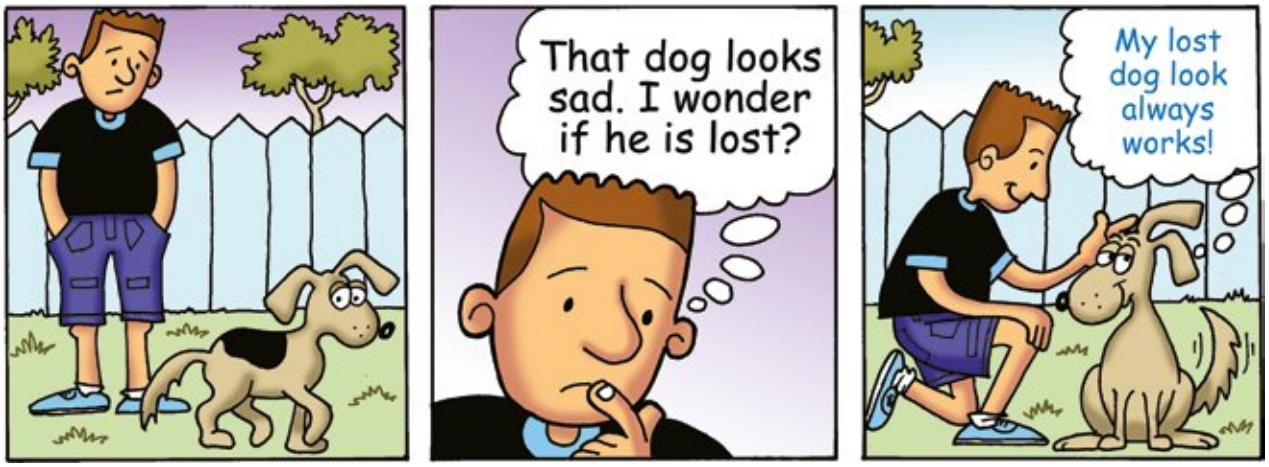

Psychology is a science. This means that everything we know about the mind, thoughts, feelings and behaviours comes from research. Research in psychology is conducted in a systematic and planned way, known as **scientific method**. Information is collected either by directly observing a person or animal's behaviour, or by conducting an experiment. This is similar to other sciences, such as biology or chemistry.

There are also many other ways of explaining human behaviour that are not based on science. Some of these approaches claim to be scientific, but are not. Some have scientific sounding names such as astrology, numerology and palmistry. These types of non-sciences are often referred to as **pseudosciences** (*pseudo* meaning fake).

psychology the systematic studies of thoughts, feelings and behaviours

scientific method a systematic and logical process of investigation to test hypotheses and answer questions based on data or observations

pseudosciences fields that are not sciences, despite having scientific sounding names or claiming to be scientific

10.2.2 Working as a psychologist

There are many areas in which **psychologists** can work; however, most psychologists specialise in one or two specific areas. These specialty areas include sport, forensic, health, counselling, clinical, neuropsychology, academic, educational and organisational psychology.

int-7051

Sport psychologists

- Help professional athletes develop psychological skills to positively influence their athletic performance and physical activity (for example, goal setting, confidence, imagery)
- Help athletes psychologically deal with the demands of competitive sport and increase motivation
- Aassist athletes to recover from injuries and to continue practising in off-peak periods

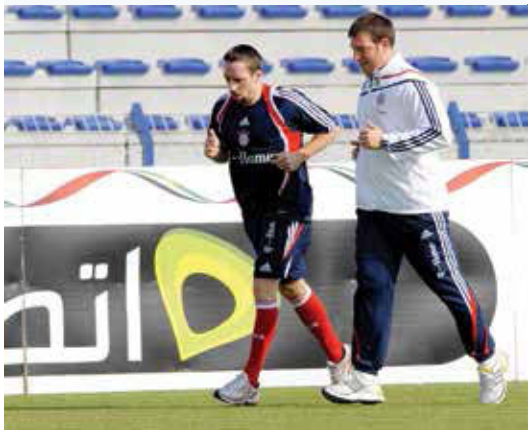

FIGURE 10.3 Sport psychologists support athletes during training and recovery.

Forensic psychologists

- Psychological assessment of criminals
- Determining diminished responsibility and insanity
- Counselling victims and eye witnesses
- **Criminal profiling**
- Researching jury behaviour
- Researching memory; for example, understanding how reliable a witness' account may be in court
- Understanding jury behaviour including potential bias by outside information or their own perceptions

Clinical psychologists

- Assessment, diagnosis and treatment of severe and non-severe mental disorders and psychological problems
- Integrate science, theory, and clinical knowledge in understanding, preventing, and relieving psychologically-based distress or dysfunction
- Promote wellbeing and personal development

Counselling psychologists

- Counselling less severe forms of psychological distress such as relationship issues, self-esteem struggles, conflicts, problems with substance abuse, career issues
- Evaluate their patients' situations, problems and issues and offer advice or coping strategies

psychologists an expert or specialist in psychology

criminal profiling a profile detailing the physical and behavioural traits of a criminal that is used by detectives and police

Neuropsychologists

- Researching how the brain and nervous system influence a person's cognition and behaviours
- Study how injuries or illnesses to the brain affect cognitive functions and behaviours.
- Rehabilitation of brain injuries (due to traffic accidents and strokes)
- Illness rehabilitation and research (due to epilepsy and dementia)

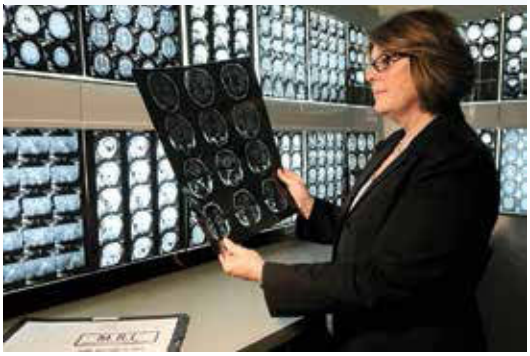

FIGURE 10.4 Neuropsychologist studying MRI (magnetic resonance imaging) scans of teenagers' brains

Organisational psychologists

- Work within industries and companies to recruit and select the most appropriate people for a position using psychological testing and behavioural interviewing

- Develop learning and training tools for individuals, teams or the entire organisation
- Coaching, mentoring and career development to improve and manage workplace performance
- Assisting in team building, effective management and leadership strategies in the workplace
- Improving productivity and morale

Health psychologists

- Research and health promotion
- Work with community members and professionals by developing educational and behavioural programs that positively influence health and wellbeing
- Estimate the distribution of disease and design public health programs
- Implement public health programs and counselling that lead people to make behavioural changes (eating disorders, exercise, substance abuse, addiction, gambling, injury/cancer prevention such as 'SunSmart')

Academic psychologists

- Working in universities lecturing, doing research and supervising students doing research

Educational psychologists

- Assisting in learning and developmental issues such as sibling rivalry, bullying, peer pressure, parenting and psychological assessment of learning disabilities
- Work closely with students (and their parents) by investigating how they learn and process information; they help children with any developmental issues or learning disabilities that are hindering their progress
- Finding ways to improve student learning outcomes and examine how emotional issues, one's attitudes, motivation, self-regulation, behaviour and self-esteem contribute to learning.

The difference between a psychologist and a psychiatrist

People who have studied psychology at university and have become experts in the study of thoughts, feelings and behaviours are called psychologists. **Psychiatrists** are also experts in these fields, but they are qualified medical doctors who can perform medical procedures and prescribe medicine to treat mental illnesses as well.

psychiatrists medical doctors that specialise in the diagnosis and treatment of medical illness

DISCUSSION

Think about the issues facing young people today that might require a psychologist. Classify these issues as to what type of psychologist would be the most appropriate to speak to.

on Resources

assesson Additional automatically marked question sets

10.2 Exercise

learnon

To answer questions online and to receive **immediate feedback** and **sample responses** for every question, go to your learnON title at www.jacplus.com.au.

Select your pathway

LEVEL 1	LEVEL 2	LEVEL 3
Questions 1, 2	Questions 3, 4	Question 5

Remember and understand

1. What is *psychology*?
2. a. What are the differences between a psychologist and a psychiatrist?
   b. State if the following roles are carried out by a psychologist or a psychiatrist?

TABLE Roles of a psychologist or psychiatrist

Role	Psychologist or Psychiatrist
Does not prescribe medications	
Specialises in abnormal behaviour	
Completes a medical degree	
Uses treatments such as counselling and therapy	
Uses treatments such as medications	

3. Name three different types of pseudoscience.

Apply and analyse

4. Look at each of the different types of psychologists. Match the following places of employment to a type of psychologist.

Type of psychologist	Places of employment
a. Organisational psychologist	A. University
b. Educational psychologist	B. Human resources, business enterprise, private practice
c. Sports psychologist	C. Clinic, hospital, health organisation such as Anticancer Council or Eating Disorders Foundation, drug rehab centres, gambling counselling centres
d. Neuropsychologist	D. Sport team, institute of sport, club
e. Academic psychologist	E. School, university, TAFE, clinic
f. Health psychologist	F. Hospital, TAC, accident rehabilitation clinic

Evaluate and create

5. Evaluate whether each example is a thought, feeling or behaviour:

TABLE Examples of thoughts, feelings or behaviours

Example	Thought, feeling or behaviour
a. being excited about going on holiday	
b. remembering your last birthday	
c. singing along to the radio	
d. being angry at your brother	
e. trying to work out a maths problem in your head	
f. sneezing	
g. dreaming	
h. getting confused because you can't work out a maths problem in your head.	

Fully worked solutions and sample responses are available in your digital formats.

10.3 The brain

LEARNING INTENTION

At the end of this subtopic you will be able to explain the human nervous system and how the hemispheres of brain work together by sharing information through the corpus callosum.

10.3.1 Nervous systems

All living animals have nervous systems. At the most basic level, simple animals, such as jellyfish, have very simple nervous systems containing only a few nerve cells. They have evolved to perform activities that lead to their survival ensuring the species is able to eat, breathe, move and reproduce.

Human beings need a more advanced nervous system to be able to perform complex activities such as problem solving, creative thinking, talking, playing football, engaging in relationships, or writing computer programs.

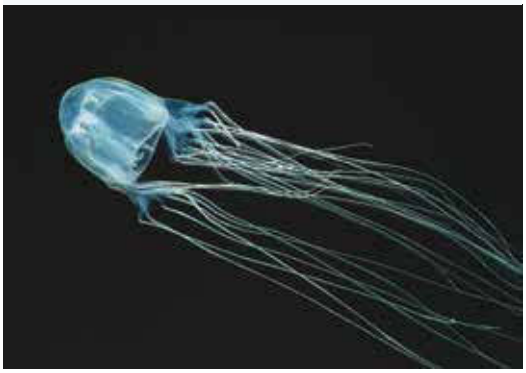

FIGURE 10.5 Jellyfish have the simplest nervous system.

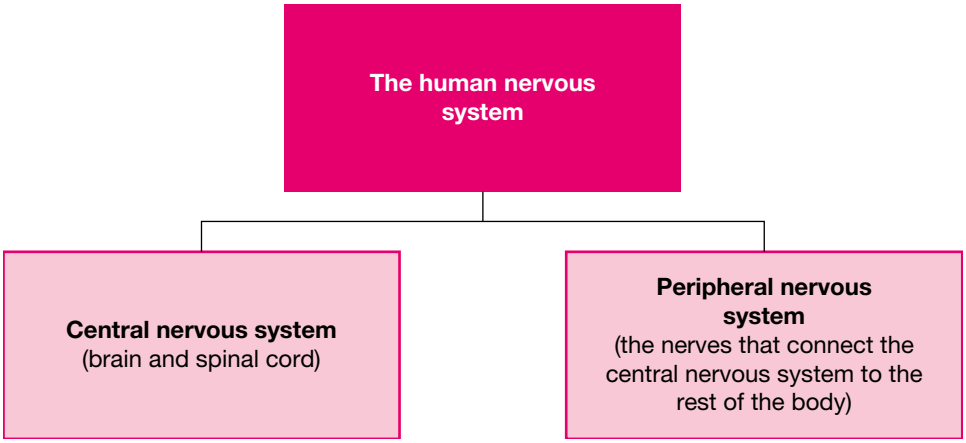

FIGURE 10.6 Humans have an advanced nervous system.

The central nervous system: The brain

The brain is soft and has the appearance of an oversized, wrinkled walnut. The average brain is the size of a large grapefruit and weighs around 1.5 kilograms. The brain has many functions including controlling movement, thinking, memory and regulating the body's internal state.

The outer layer of the brain, the **cerebral cortex**, is a very important part of the brain. The cerebral cortex is bigger in humans, compared to all other animals. The roles of this part of the brain include problem solving, memory, **personality**, judging, planning, learning, logical reasoning and decision making.

cerebral cortex the outer layer of the brain, which processes information and is linked to memory and problem solving

personality the combination of characteristics or qualities that form an individual's distinctive character

The cerebral cortex is divided into two halves called **cerebral hemispheres**. The left cerebral hemisphere is mainly responsible for the functioning of the right side of the body and the right cerebral hemisphere is mainly responsible for the functioning of the left side of the body.

Each hemisphere also has other specialised functions, as are listed below. However, it is important to recognise that despite these types of specialisation, the two hemispheres share information using the **corpus callosum** and function interactively.

cerebral hemispheres the two halves of the cerebral cortex, both responsible for different ways of thinking

corpus callosum the part of the brain that connects the two hemispheres, allowing them to function interactively

ewbk-6429

int-8133

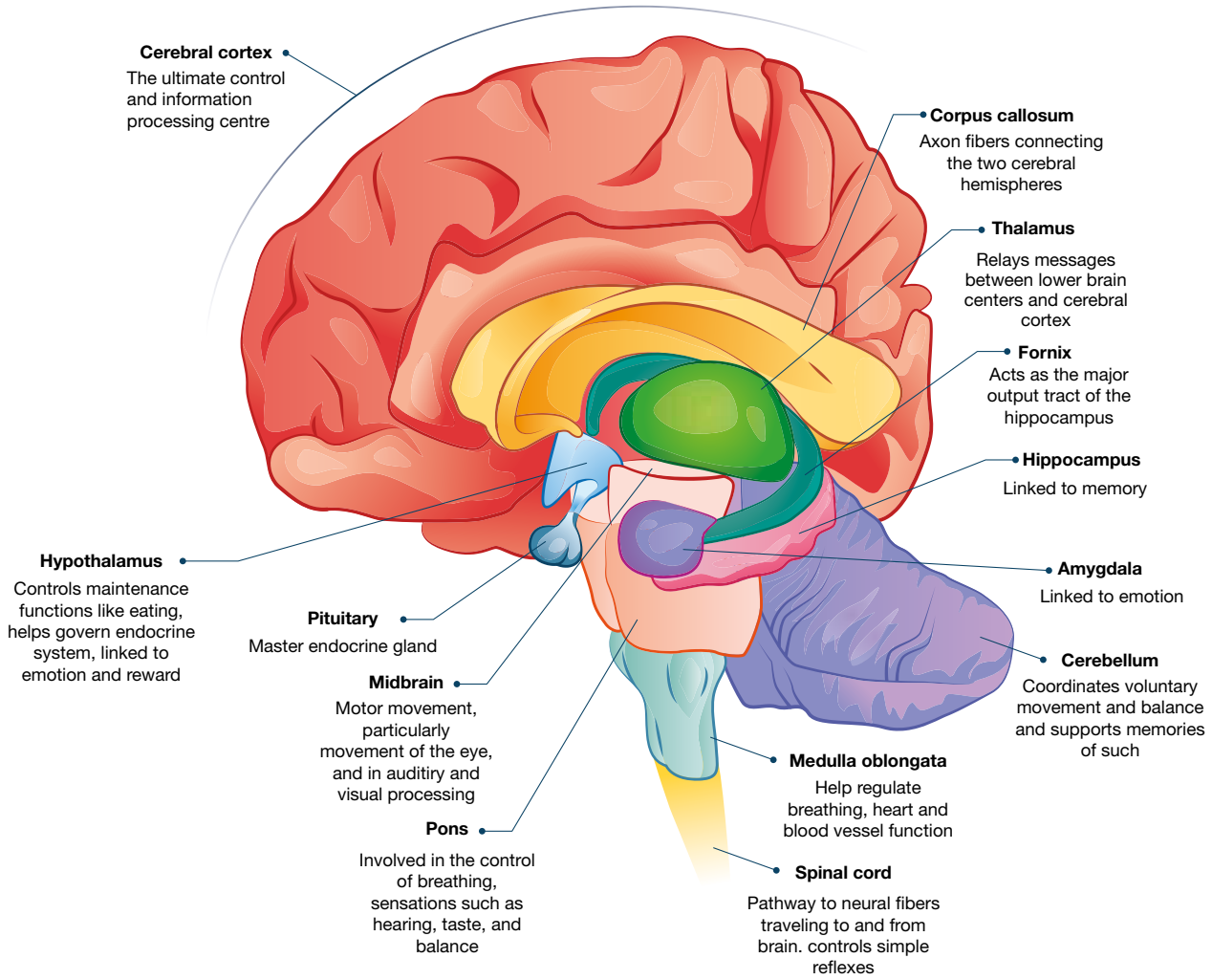

FIGURE 10.7 Parts of the brain. Note the corpus callosum is a bridge of nerve fibres that connects the left and right hemispheres of the brain.

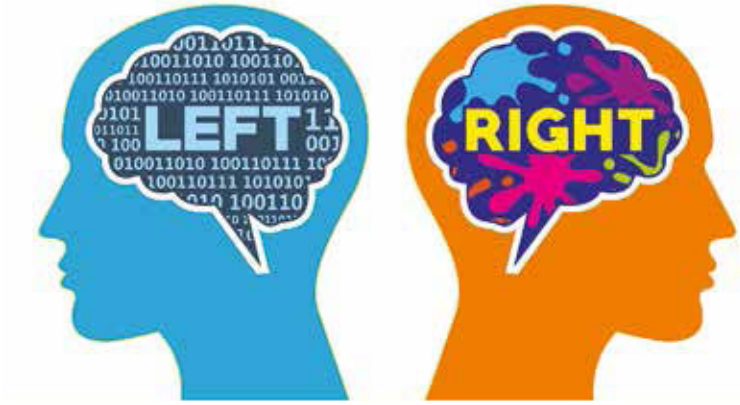

FIGURE 10.8 The left and right brain have different specialisations but work together.

TABLE 10.1 Specialisations of the left and right hemisphere of the human brain

Left hemisphere	Right hemisphere
• Control of the right side of the body • Production and comprehension of • Language • Mathematical skills • Logical thinking and problem solving • Reasoning	• Control of the left side of the body • Non-verbal tasks • Visual/spatial tasks; for example, jigsaw • Puzzles and reading maps • Creativity • Music • Appreciation of beauty • Fantasy and dreams

ACTIVITY: What are your strengths and weaknesses at school?

Do you think that you have:

- dominant left brain
- dominant right brain
- balanced brain?

Take this questionnaire to find out.

Choose the one sentence that is more true (A or B) for each question. Do not leave any blanks, and tick only ONE answer per question.

1	**(A)**	It is fun to take risks.	☐
	(B)	I have fun without taking risks.	☐
2	**(A)**	I look for new ways to do old jobs.	☐
	(B)	When one way works well, I don't change it.	☐
3	**(A)**	I begin many things that I never finish.	☐
	(B)	I finish something before I start something new.	☐
4	**(A)**	I'm not very imaginative in my work.	☐
	(B)	I use my imagination in everything I do.	☐
5	**(A)**	I can analyse what is going to happen next.	☐
	(B)	I can sense what is going to happen next.	☐
6	**(A)**	I try to find the best way to do something.	☐
	(B)	I try to find different answers to problems.	☐

7	(A)	My thinking is like pictures going through my head.	☐
	(B)	My thinking is like words going through my head.	☐
8	(A)	I agree with new ideas before other people do.	☐
	(B)	I question new ideas more than other people do.	☐
9	(A)	Other people don't understand how I organise things.	☐
	(B)	Other people think I organise well.	☐
10	(A)	I plan time for doing my work.	☐
	(B)	I don't think about the time when I do work.	☐
11	(A)	When I am making a hard decision, I choose what I know is right.	☐
	(B)	When I am making a hard decision, I choose what I feel is right.	☐
12	(A)	I do easy things first, and leave important things until later.	☐
	(B)	I do the important things first, and leave the easy things until later.	☐

To score:

- Give yourself one point for each time you answered A for questions: 1, 2, 9, 12.
- Give yourself one point for each time you answered B for questions: 4, 5, 10, 11.
- Add all points up. (*Note:* Some questions score 0 for middle/equal brain.)

What does this score mean?

If you scored:

0–1	Strong left brain
2–3	Moderate left brain
4–5	Middle/equal brains
6–7	Moderate right brain
8	Strong right brain

on Resources

eWorkbooks What are your strengths and weaknesses at school? (ewbk-6433)
Investigating neurons (ewbk-6431)

assesson Additional automatically marked question sets

10.3 Exercise

learnon

To answer questions online and to receive **immediate feedback** and **sample responses** for every question, go to your learnON title at www.jacplus.com.au.

Select your pathway

LEVEL 1	LEVEL 2	LEVEL 3
Questions	Questions	Questions
1, 2, 4	3, 5	6, 7

Remember and understand

1. Describe the structure of the human brain.
2. Identify whether the following are the role of the left or right hemisphere of the brain.

TABLE Activities of left or right hemisphere of the brain

Activity	Left or right hemisphere of the brain
Creativity	
Control of the left side of the body	
Reasoning	
Visual-spatial tasks	
Control of the right side of the body	
Language	

3. Describe two main functions of the nervous system.
4. MC What is the role of the corpus callosum?
   A. Sends sensory information to the brain
   B. Connects the brain to the spinal cord
   C. Connects the left and right hemispheres
   D. Sends motor information from the brain to the rest of the body

Apply and analyse

3. What are the main differences between the left and right hemispheres of the brain?
4. Tom was in a car accident. He hit his head, and now he has trouble speaking; however, he has no problems doing jigsaws or reading maps. What part of the brain might Tom have damaged?

Evaluate and create

7. Using the following, construct a target map on brain dominance. Place the roles of the left hemisphere in the inner ring and the roles of the right hemisphere in the outer ring.
   - Writing the music for song lyrics
   - Balancing incoming and outgoing money from your bank account
   - Painting your fingernails with nail polish
   - Working out how much change you will get when shopping
   - Dancing to music
   - Reading a magazine
   - Discussing your problems with your best friend
   - Singing your favourite song

Fully worked solutions and sample responses are available in your digital formats.

10.4 Intelligence

LEARNING INTENTION

At the end of this subtopic you will be able to recognise that intelligence cannot be directly measured and be able to describe multiple intelligences proposed by a psychologist named Howard Gardner.

10.4.1 What is intelligence?

What do we mean when we use the word **intelligence**? Do the words 'brainy', 'smart', 'bright' and 'clever' come to mind? Psychologists' definitions of intelligence range from 'intelligence is what intelligence measures' to definitions such as 'a psychological potential to solve problems or to fashion products that are valued in at least one cultural context'.

intelligence has no agreed definition — some definitions include: 'the ability to learn and solve problems' and 'the capacity for logic, understanding, self awareness and creativity'

There are so many definitions because intelligence cannot be directly observed. Therefore, psychologists rely on observations of behaviour that they believe to be associated with intelligence. However, intelligence does have many common

aspects, such as the ability to learn from experience, to reason, to solve problems, to deal with people and objects, and to adapt effectively to an environment.

It is generally accepted that intelligence seems to include a general ability that underlies a wide variety of human behaviour, and also includes other more specific abilities — memory, reasoning, use of language and numeracy — that are probably independent of one another.

In the past, research on intelligence focused on designing and implementing intelligence tests to calculate IQ scores; however, more recently, research does not rely so heavily on intelligence tests.

A major reason for this is the recognition that intelligence is broader than what those tests assess. There has been a shift towards studying how people solve a problem rather than what their answer actually is.

It is always fun to do an intelligence test to find out your IQ, though. Just remember that there are a lot of problems associated with these tests — so you shouldn't take the results too seriously. The average IQ is 100 (a range from 90 to 109). A genius is classified as someone with an IQ of more than 145.

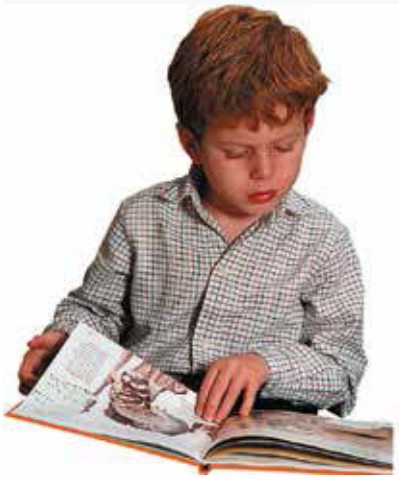

FIGURE 10.9 Intelligent is often used interchangeably with 'smart' or 'brainy'. However, there are many different definitions of intelligence.

ACTIVITY: Explore different IQ tests — what they measure and how they are used

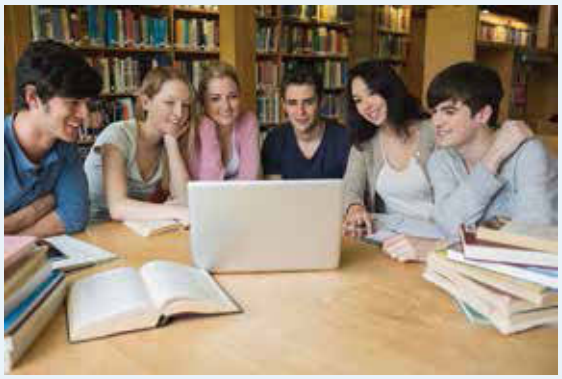

The most common types of IQ tests are:

- Stanford-Binet Intelligence Scale
- Universal Nonverbal Intelligence
- Differential Ability Scales
- Peabody Individual Achievement Test
- Wechsler Individual Achievement Test
- Wechsler Adult Intelligence Scale
- Woodcock Johnson III Tests of Cognitive Disabilities.

CASE STUDY: Mensa

Mensa is an organisation for people with an IQ in the top 2% of the population. It accepts people of all ages and professions, and in Australia, around one third of Mensa's members are children. Seven of them are aged under four. The Academy Award-winning actress Geena Davis is a member, as is Jean Auel, the bestselling author of many books including Clan of the Cave Bear and Valley of the Horses.

10.4.2 Gardner's theory of multiple intelligences

One current theory of intelligence was proposed by a psychologist named Howard Gardner. He proposed that we do not have just one intelligence; we have a variety of intelligences. Everyone has a combination of each of these intelligences, but in different quantities. This theory explains individual strengths and weaknesses.

Table 10.2 describes each of the intelligences proposed by Gardner.

It is important to know which intelligences we score high, medium and low on. This knowledge enables us to enhance our strengths, and work on and challenge our weaknesses.

Did you know that even identical twins have different amounts of each intelligence? They are not as identical as we first thought!

TABLE 10.2 Types of intelligence

Type of intelligence	People who are strong in this intelligence:
Verbal/Linguistic	• like to read, write and tell stories well • are good at memorising names, places and trivia and learn best by saying, hearing and seeing words • have highly developed auditory skills • think in words rather than pictures.
Logical/Mathematical	• can manipulate numbers, quantities and operations, the way a mathematician does • like to do experiments, figure things out, work with numbers, ask questions and explore patterns and relationships • are good at maths, reasoning, logic and problem solving
Bodily/Kinaesthetic	• can control body movements and handle objects skilfully • express themselves through movement • have a good sense of balance and eye–hand coordination (e.g. ball play, balancing beams)
Musical/Rhythmic	• can produce and appreciate music • think in sounds, rhythms and patterns • are good at singing, whistling, playing musical instruments, recognising tonal patterns, composing music and remembering melodies
Visual/Spatial	• tend to think in pictures and need to create vivid mental images to retain information • enjoy looking at maps, charts, pictures, videos and movies, and have a good sense of direction • are good at puzzles, reading, writing, sketching, painting, and creating visual metaphors and analogies (perhaps through the visual arts)
Intrapersonal	• can self-reflect and be aware of their inner state of being • are good at recognising their own strengths and weaknesses • have an awareness of their inner emotions
Interpersonal	• can relate to and understand others • try to see things from other people's points of view in order to understand how they think and feel • are great organisers and generally try to maintain peace in group settings and encourage cooperation

(continued)

Type of intelligence	People who are strong in this intelligence:
Naturalist	• like to be outside, with animals, geography and weather; interacting with the surroundings • are good at categorising, organising a living area, planning a trip, preservation and conservation

on Resources

eWorkbooks Multiple intelligences (ewbk-6435)
Types of intelligence (ewbk-6437)

assesson Additional automatically marked question sets

10.4 Exercise

learnon

To answer questions online and to receive **immediate feedback** and **sample responses** for every question, go to your learnON title at www.jacplus.com.au.

Select your pathway

LEVEL 1	LEVEL 2	LEVEL 3
Questions 1, 4	Questions 2, 3	Question 5

Remember and understand

1. Define intelligence in your own words.
2. Name and describe each of Gardner's multiple intelligences in your own words.

Apply and analyse

3. Match each of the following professions to the most likely intelligence that would be required.

Professions	Intelligence
a. Athlete, ballet dancer, football player, gymnast, actor	**A.** Interpersonal
b. Counsellor, doctor, nurse, psychic	**B.** Logical/mathematical
c. Singer, musician, composer sound engineer	**C.** Visual/spatial
d. Poet, journalist, author, English teacher	**D.** Naturalistic
e. Zoologist, ecologist, scientist	**E.** Musical/rhythmical
f. Welfare worker, psychologist, nurse, teacher, police officer	**F.** Bodily/kinaesthetic
g. Maths teacher, accountant, engineer, scientist	**G.** Verbal/linguistic
h. Pilot, artist, tight rope walker, meteorologist	**H.** Intrapersonal

4. **a.** Brainstorm words that mean *intelligent*.
   b. Brainstorm and write down all the stereotypes used about intelligent people.

Evaluate and create

5. SIS Construct a PMI chart on the issues of measuring intelligence.

Fully worked solutions and sample responses are available in your digital formats.

10.5 Emotions and communication

LEARNING INTENTION

At the end of this subtopic you will be able to describe ten basic human emotions and be able to recognise that stress can be both a positive and negative experience and that developing emotional intelligence is an important factor in a successful life.

10.5.1 Experiencing emotions

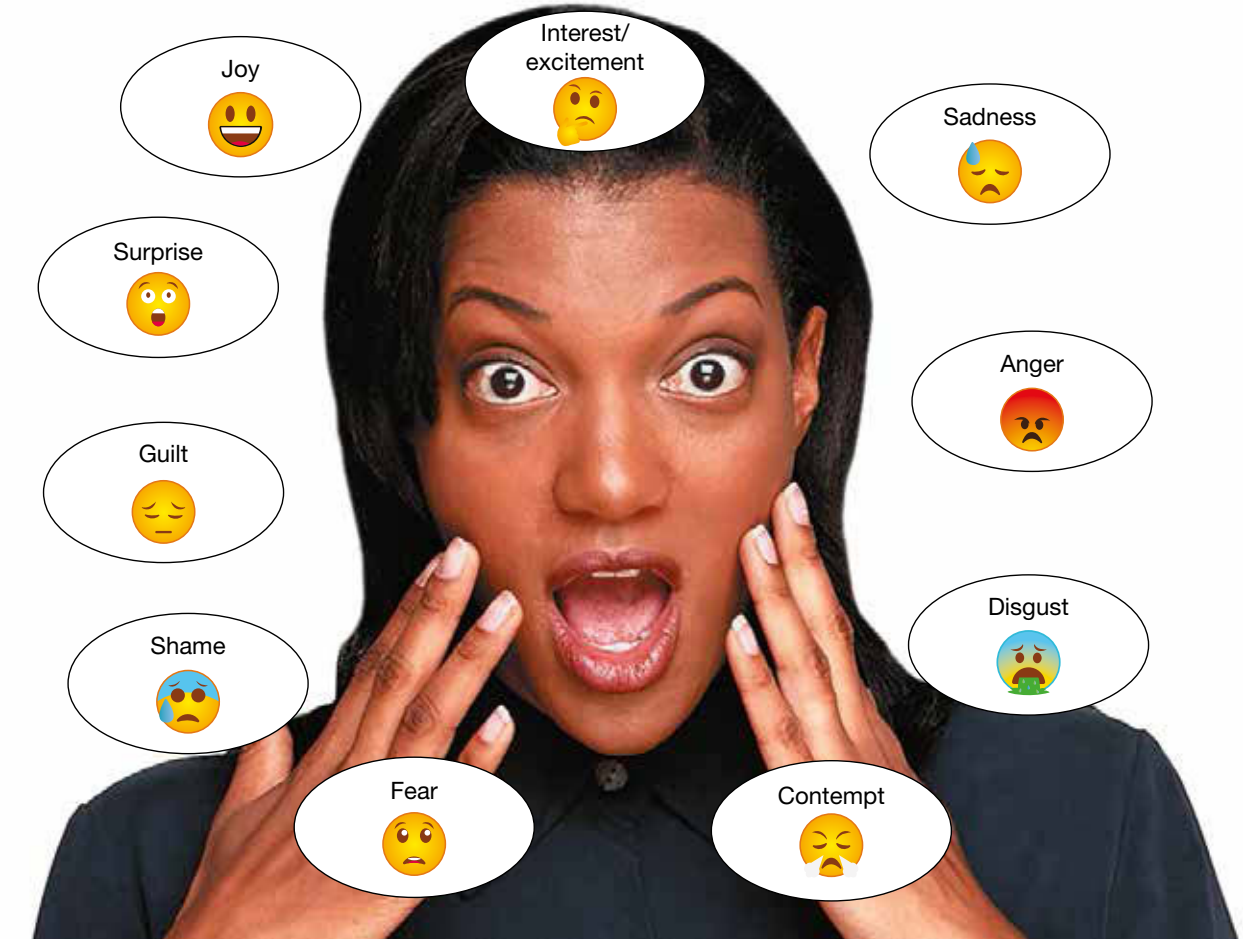

FIGURE 10.10 The ten basic emotions

We all experience **emotions** such as happiness, anger, fear, interest, disgust, surprise and sadness. We can also recognise these emotions in other people through their behaviours, their facial expressions, body language and what they say. Emotions are partly formed through experience and partly through maturation (genetics).

Emotion is defined as a complex pattern of bodily and mental changes, including physiological **arousal**, feelings, cognitive processes, and behavioural responses to a personally significant situation. Researchers believe that there are ten basic emotions that humans experience. Most of these emotions are present in infancy. It is suggested that all other emotions are combinations of these ten basic ones.

emotion a complex pattern of bodily and mental changes

arousal the state of being physiologically or psychologically activated

10.5.2 Expressing emotions

Emotions can be expressed verbally as in 'I feel happy today' or nonverbally (communication without words). There are various types of nonverbal communication, including **kinesics** (body language) and **personal space**.

Kinesics

Kinesics is the use of body language, body movements, posture, gestures and facial expressions to communicate information. We all use body language to communicate our thoughts and feelings, although we may not be aware of it at the time. For example, when we are irritated, we may tense our bodies, press our lips together and turn away. Facial expressions are usually culturally universal. A smile in China means the same thing as it does in Australia.

Usually we are fairly good at reading other people's nonverbal communication. We read and interpret their facial expressions, body movements and posture.

We all have hard-to-control facial muscles that show our true emotions and that are hard to conceal. It is useful to be able to read feelings that 'leak through' via subtle facial expressions, body movements and posture.

- Lifting just the inner part of your eyebrows, which few people do consciously, reveals stress and worry.
- Eyebrows raised and pulled together signal fear.
- A pretend smile often continues for more than four or five seconds, by which time most real smiles have ended.
- Fidgeting may reveal anxiety or boredom.
- Lack of eye contact, looking up to the right and touching the face (especially around the mouth) are all well-known signs of lying.

Next time you are speaking to someone, consciously pay attention to their body language. What are they saying nonverbally? Is it consistent with what they are saying verbally?

kinesics the study of body language as a type of non-verbal communication

personal space the space within a small distance of a person

ACTIVITY: Analysing facial expressions

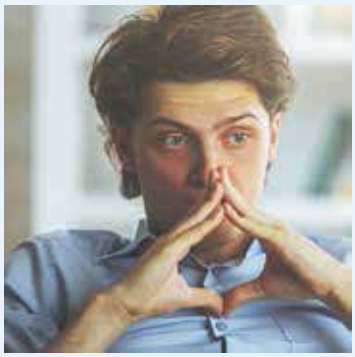

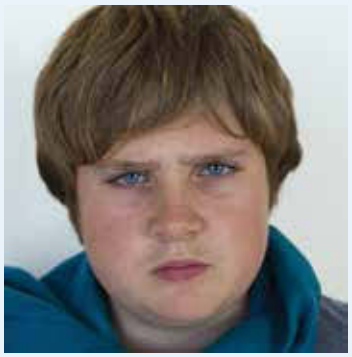

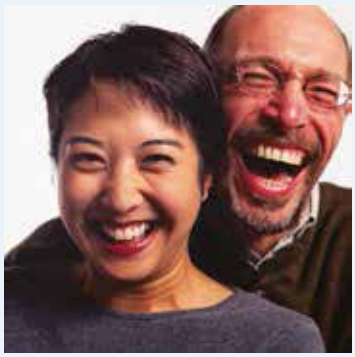

Look at different emotional expressions to see which emotion fits which face. Look at the eyebrow and overall expressions of the face. What emotions are these people expressing, and how can you tell if the emotions are genuine?

Personal space

Personal space is another form of nonverbal communication. It is the small, invisible physical area immediately surrounding our body that is regarded as our own personal territory. The size of our personal space varies according to factors such as our cultural background, mood, who we are with, what we are doing and where we are. The four different zones of personal space are shown in table 10.3.

TABLE 10.3 The four different zones of personal space

Zone	Distance	Interaction activity	People allowed into the zone
Intimate	0–0.5 metres	Informal, physical contact may be involved with someone close, in public or private	Close family and friends, partner, girlfriend/boyfriend
Personal	0.5–1.5 metres	Informal in public; for example, at a party or at school	Friends
Social	1.5–3.5 metres	More formal talking; for example, with people at work who are not close friends	People you don't know very well
Public	More than 3.5 metres	Formal talking with someone you don't know, perhaps in large groups or crowds	Strangers

DISCUSSION

Do you remember the social/physical distancing rules introduced during the COVID-19 pandemic? How did they make you feel? Do you have a different sense of personal space now, after living with these rules?

10.5.3 Stress

Stress occurs any time that we must change in order to fit in with an environment. However, not all stress is bad.

Lots of life experiences cause stress, including school pressures, relationship problems, financial issues, travel, sports, a new job, mountain climbing, starting new relationships and other pleasant events.

Your body reacts to stress in the same way every time. Your nervous system causes your body to be alert or aware of the environment. Signs of alertness include increased heart rate, respiration rate, blood pressure and dilation (enlarging) of pupils. Perspiration also increases, your mouth gets dry and your appetite decreases. Do these signs sound familiar?

Can you think of examples where feeling stress is appropriate, or even beneficial? Stress is the body's response to changes that create challenging demands. Many professionals believe that there is a difference between what we perceive as positive stress (eustress), and negative stress (distress).

ACTIVITY: Analysing stress

Many young people encounter large amounts of stress. In small groups, complete the following.

a. Brainstorm the kinds of stressful situations young people may encounter in their life. Write these situations onto small pieces of paper.
b. Divide the situations into three categories:
   i. Very stressful
   ii. Quite stressful
   iii. Slightly stressful.
c. Choose one stressful situation from each category.
d. Answer the following for each of the three stressful situations the group chose.
   i. Who could help a young person cope with this situation?
   ii. Would this situation be perceived as positive stress or negative stress?
   iii. Describe a strategy they may use to help young people cope with this situation.

10.5.4 Emotional intelligence

While one way to measure intelligence was through IQ testing, another category of intelligence that has become widely recognised is emotional intelligence (also known as emotional quotient or EQ). High emotional intelligence allows people to better understand, empathise and negotiate with people, and is typically strongly developed in people in leadership roles, as they have the ability to understand, interpret and manage their own emotions as well as the emotions of others. Emotional intelligence is divided into five broad categoriesas shown in the figure 10.11.

Interestingly, psychologists believe that levels of EQ are far more important for success in life, including career success, than IQ levels.

FIGURE 10.11 The five broad categories of emotional intelligence

Self-awareness	• recognition of one's own emotions and how they can be managed; this has strong links to ideas of self-worth and capabilities
Self-regulation	• the ability to take control of emotions as one experience them and is linked to trustworthiness, conscientiousness, adaptability and being open to new ideas
Motivation	• a desire to improve, or to show commitment, initiative or optimism
Empathy	• the ability to recognise other people's emotions
Social skills	• an ability to communicate effectively to manage conflict, build relationships for collaboration and cooperation, and to lead and inspire

on Resources

Interactivity Emotional intelligence (int-8134)

eWorkbook Emotions (ewbk-6439)

assessON Additional automatically marked question sets

10.5 Exercise

learnON

To answer questions online and to receive **immediate feedback** and **sample responses** for every question, go to your learnON title at www.jacplus.com.au.

Select your pathway

LEVEL 1	LEVEL 2	LEVEL 3
Questions	Questions	Questions
1, 2, 4	3, 5, 8	6, 7

Remember and understand

1. What are the ten basic emotions?
2. The following are characteristics of the zones of personal space. Determine which zone is being described.

TABLE Zone of personal space

Description	Zone of personal space
Within a distance of 1.5–3.5 metres	
Friends are allowed into this zone	
Informal interactions in public	
Close family and friends are allowed into this zone	
Should be at a distance of more than 3.5 metres	
Formal interactions with people you are not friends with	

3. **MC** When does stress occur?
   A. Only when you are thinking about stressful things
   B. When we are in a familiar environment
   C. When we are being ourselves in an unfamiliar environment
   D. When we must change to fit in with an environment.

Apply and analyse

4. Is body language culturally universal? Explain how body language tells us about someone's emotional state.
5. How does EQ differ from IQ?
6. Explain how stress can be harmful and yet helpful at the same time.

Evaluate and create

7. **SIS** Research how stress management, exercise and relaxation can help someone cope with stress. Present your findings in a poster.
8. **SIS** Starting with the theme 'Emotions' in the centre, create a cluster map to sort the emotions below into positive ones and negative ones. You may add other emotions to your cluster map.
   Happy, sad, guilty, anxious, excited, pleased, apprehensive, confused, contented, bewildered, calm

Fully worked solutions and sample responses are available in your digital formats.

10.6 Sleep and sleep disorders

LEARNING INTENTION

At the end of this subtopic you will be able to recognise the two types of sleep (REM and NREM), be able to describe insomnia as a sleep disorder common across all age groups, and you will have learnt that sleep walking and nightmares are examples of a sleep phenomenon.

10.6.1 Types of sleep: REM and NREM sleep

Every animal, including humans, needs sleep. In fact, we sleep for one-third of our lives. Sleep is a very important, complex process involving two different types of sleep:

- **Rapid eye movement sleep (REM sleep)** occurs throughout the night, and is about 20 percent of our sleep time. This type of sleep involves the eyes moving around rapidly (while the eyelids are closed), muscle twitching and irregular breathing. It is during REM sleep that people dream. However, people remember their dreams only if they awaken during this stage of sleep. People sleep for a total of about 90 minutes each night in REM sleep, and periods of REM sleep get longer as the night progresses.

rapid eye movement sleep (REM sleep) a stage of sleep characterised by the repetitive, brief and erratic movements of the eyeballs under eyelids

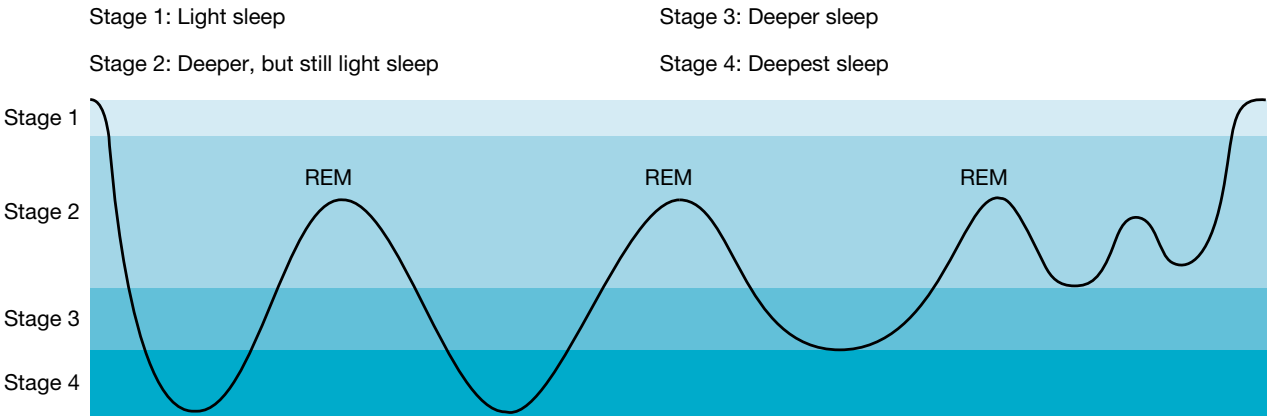

FIGURE 10.12 The four stages of sleep; REM sleep occurs after stage 2 throughout the period of sleep.

- **Non-rapid eye movement sleep (NREM sleep)** is the remainder of a night's sleep (about 80% of our sleep time). In NREM sleep there is no observable movement of the eyes behind the eyelids, the body is still and there are no bodily movements. NREM sleep is divided into four stages, from a very light sleep (stage 1) to a very deep sleep (stage 4).

non-rapid eye movement sleep (NREM sleep) stages of sleep characterised by the absence of rapid eye movements

A sleep cycle starts by going from stage 1, to stage 2, to stage 3, to stage 4 sleep. In the first few cycles of sleep, people spend about 30 minutes in stage 4 sleep. They then go into stage 3 sleep and then stage 2 sleep. Sleepers do not usually go into stage 1 sleep again, but go into REM sleep, the second type of sleep. Most people have four to five sleep cycles each night. During the night, people go into stage 1 sleep only when they are falling asleep or waking up.

Today, smart watches can use our heart rate as a way to measure and record how much of our sleep we spend in each cycle. Tracking sleep cycles gives us good insight into the quality of our sleep.

TABLE 10.4 Characteristics of sleep stages

	Characteristics	What happens to the body?	If woken, how does the person react?	Is the person easily woken?
Stage 1	This is a light sleep, just after we 'doze off'.	The body relaxes, the heart slows down, body temperature drops slightly and breathing can become irregular.	Most people say that they were not fully asleep.	People are often still aware of external noises.
Stage 2	This is deeper, but is still light sleep.	The heart rate reduces further and there is a noticeable drop in body temperature.	Many people report that they were not fully asleep.	People can still react to loud or disruptive external stimuli.
Stage 3	This is a deeper sleep.	Heart rate and breathing tend to be slow, regular and relaxed.	People often report being asleep.	People are less likely to be affected by external stimuli.
Stage 4	This is the deepest stage of sleep.	There is a lower body temperature and a slower heart rate.	People take up to 10 minutes to become fully aware of their surroundings.	People are very difficult to wake at this stage of sleep.

10.6.2 Sleep disorders and phenomena

Sleep problems that disrupt the normal NREM–REM sleep cycle, including the onset of sleep, are called **sleep disorders**. Most can be successfully treated. **Insomnia** is one form of sleep disorder.

Sleep issues are common for all age groups. Studies show that 40% of Australians don't get enough sleep. Approximately 30% of the adult population suffer from insomnia and 10% from chronic insomnia, making it the most common sleep disorder. This is followed by sleep apnea. In 2018, approximately 3–7% of men and 2–5% of women had sleep apnea, with over 100 million sufferers worldwide.

A **sleep phenomenon** is a normally-occurring behaviour at night that usually happens during childhood. Examples of sleep phenomena include sleepwalking, sleep talking, nightmares and night terrors.

sleep disorders problems that disrupt the normal sleep cycle

insomnia a sleep disorder whereby a person has difficulty either falling asleep or staying asleep

sleep phenomenon behaviours that occur at night including sleepwalking, sleep talking, nightmares and night terrors

symptoms physical or psychological features of a disease or disorder

somnambulism another word for sleepwalking

Insomnia

There are two types of insomnia:

i difficulty falling asleep (sleep onset)
ii difficulty staying asleep (sleep maintenance).

Insomnia is a disorder that results in a person not getting enough sleep each night. Some **symptoms** of this disorder include the failure to fall asleep within 30 minutes, wakening for longer than 30 minutes during the night, a consistently reduced amount of sleep and constantly feeling tired.

Psychologists believe possible causes of this disorder include stress and anxiety, pain, alcohol or drug use, jet-lag and shift work (a disruption to the normal sleep cycle). Possible treatments are medication (but not long term), relaxation and meditation, stress management and sleep hygiene practices. Sleep hygiene practices are regular routines carried out before going to bed, for example, having a warm shower, brushing your teeth and going to the toilet.

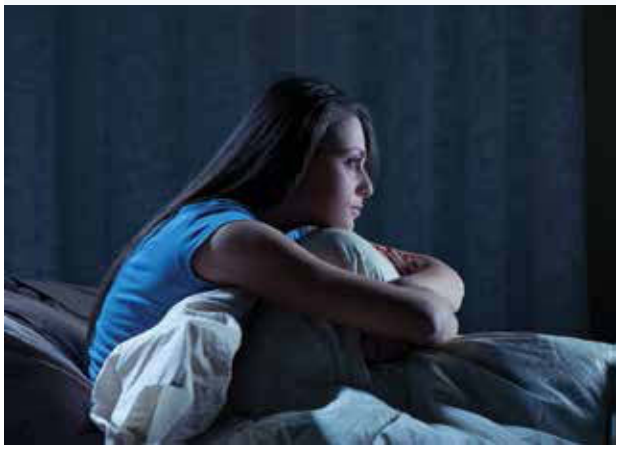

FIGURE 10.13 Insomnia is a sleep disorder that causes great distress.

Sleepwalking

Another name for sleepwalking is **somnambulism**. Somnambulism is walking while asleep and sometimes conducting routine activities such as dressing or going to the toilet.

Somnambulism occurs most often in children, but is not uncommon in adults during times of high stress. It occurs in stages 3 and 4 NREM sleep (deep sleep) and for 5–30 minutes at a time. Symptoms include poor coordination and incoherent language. People engaging in sleepwalking are usually unresponsive to the environment, and have a blank stare on their face. They rarely report remembering their night-time activities.

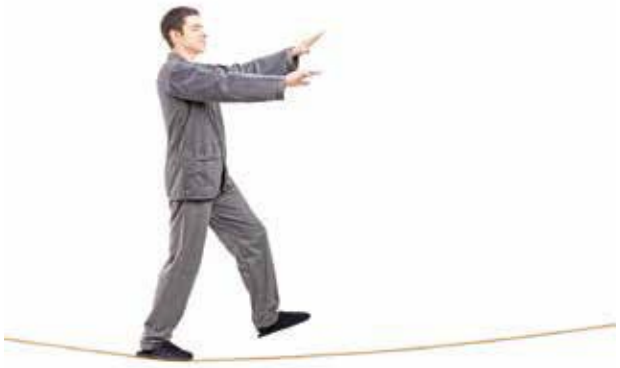

FIGURE 10.14 It is a myth that it is dangerous to wake someone who is sleepwalking. In reality, it is difficult to wake sleepwalkers because they are in a deep sleep, but it is not dangerous.

Nightmares

A nightmare is an unpleasant dream with content that is frightening and upsetting to the dreamer. Nightmares are remembered vividly, and happen during REM sleep. Common themes in nightmares are helpless terror, threatening situations, escaping and falling. Many people wake during their nightmare because of the upsetting content. The body is stationary, and paralysed (during REM sleep), and there is no indication whether the dream has pleasant or frightening themes. Nightmares occur more commonly in children than adults, and females are twice as likely to have nightmares as males. Nightmares happen at times of high stress, fatigue or personal trauma; however, experts are not entirely sure why people have nightmares.

ACTIVITY: Researching narcolepsy

Research narcolepsy. Find out the symptoms, causes and treatment of this disorder.

on Resources

Weblink Sleep Health Foundation

assesson Additional automatically marked question sets

10.6 Exercise

learnon

To answer questions online and to receive **immediate feedback** and **sample responses** for every question, go to your learnON title at www.jacplus.com.au.

Select your pathway

LEVEL 1	LEVEL 2	LEVEL 3
Questions	Questions	Question
1, 2, 3	4, 5	6

Remember and understand

1. What is the difference between REM and NREM sleep?
2. What is the difference between a sleep disorder and a sleep phenomenon?
3. When do nightmares and sleepwalking usually occur?

Apply and analyse

4. What is a sleep phenomenon? Name and describe one sleep phenomenon.
5. The following are characteristics of the four stages of sleep. Decide which stage is being described.

TABLE Characteristics of the different stages of sleep

Sleep characteristic	Stage of sleep
Body temperature is low and heart rate is slow	
People are often still aware of external noises	
If woken, people often report being asleep	
A light sleep, just after 'dozing off'	
There is the first notable drop in body temperature	
People are very difficult to wake during this stage	

Evaluate and create

6. Describe the four stages of sleep. Draw a diagram to show the progression through each stage during the night and label when sleep disorders and sleep phenomenons are likely to occur.

Fully worked solutions and sample responses are available in your digital formats.

10.7 Psychopathology

LEARNING INTENTION

At the end of this subtopic you will be able to describe different types of mental disorders, their symptoms and their treatments.

10.7.1 Symptoms, diagnosis and prevalence

In Australia, it's estimated that 45% of people will experience a mental health condition in their lifetime. This may make people behave in a way that is unusual, abnormal or different to what is expected in society. Clinical psychologists investigate, diagnose and treat these behaviours. They are often signs or symptoms of underlying mental disorders or **psychopathology**. A mental disorder is a significant impairment in psychological functioning. These psychological problems can be grouped into broad categories with common symptoms.

There are three important terms that need to be understood when discussing mental disorders.

- *Symptoms* or signs are the characteristics that allow a psychologist to diagnose a mental disorder.
- A *diagnosis* involves putting a label on a set of symptoms. This is similar to what happens when you go to the doctor if you are feeling unwell. For instance, Sally goes to her doctor because she has a cough, runny nose and sore throat (symptoms), so the doctor labels or diagnoses her illness as a cold. Similarly, Jake goes to a psychologist because he is sad, has feelings of hopelessness and has trouble getting out of bed (symptoms). The psychologist may diagnose Jake as suffering from **depression**.
- The word **prevalence** refers to how common a disorder is within the community. *Prevalence* can be expressed as either a percentage or a proportion. For example, the prevalence of phobias is between 9–11% of the community, and one in every 100 people suffers from **schizophrenia**.

Phobias

The NIMH (National Institute of Mental Health) defines a **phobia** as an intense or irrational fear of something that poses little or no risk. Objects such as snakes, spiders, and confined spaces often serve as triggers for phobias. In most cases, people know that their fears are unreasonable or excessive but they are unable to control them.

Examples of phobias include:

- agoraphobia — a fear of open spaces; people with agoraphobia find it very difficult, if not impossible, to go to the letterbox or to go out shopping
- ablutophobia — a fear of washing or bathing
- acrophobia — a fear of heights.

Phobias can be associated with nearly any object or situation. Everyone has a few fears but these are not necessarily phobias. Common fears are a fear of heights, closed spaces, or bugs and crawly things. A phobic disorder differs from such common fears in that it produces overwhelming anxiety and a need to escape the object or situation. Phobias often interfere with normal daily functioning, which is when the help of a professional is enlisted to help the individual finds ways to successfully cope and deal with their phobia.

Symptoms of a phobia include: hyperventilation, vomiting, fainting, sweating uncontrollably, increased heart rate and shaking, as well as nausea and hot flushes. In extreme cases, people work very hard avoiding those objects that cause them fear.

psychopathology the scientific study of mental disorders

depression lasting and continuous, deeply sad mood or loss of pleasure

prevalence the percentage or proportion of the population that have a certain illness or disorder

schizophrenia a disorder that affects a person's ability to think, feel and behave clearly

phobia an intense or irrational fear of something that poses little or no threat

Recent statistics suggest that an estimated 19.3% of adolescents have a specific phobia, and an estimated 0.6% have severe impairment as a result of the phobia (NIMH, 2017). The prevalence of specific phobia among adolescents was higher for females (22.1%) than for males (16.7%).

Treatment of phobias include: therapy or **anti-anxiety drugs**. Therapies aim to associate the feelings of being calm and relaxed with the presence of the feared object, so eventually the person is no longer afraid of the object. A combination of therapies is usually successful in treating and curing phobias. Cognitive Behaviour Therapy (CBT), a form of psychotherapy, can help people change unhealthy ways of thinking, feeling and behaving by equipping sufferers with practical self-help strategies, greatly improving their quality of life.

DISCUSSION

Agoraphobia comes from the Greek words *agora*, which means 'marketplace', and *phobia*, which means fear; literally, fear of the marketplace. Consider the names of other phobias to work out their meanings.

Depression

Depression is a mood disorder that can affect a person's daily life, usually involving intense feelings of sadness, loss, and/or anger. According to Beyond Blue (2019), around 1 million Australian adults have depression, and over 2 million have **anxiety**, making anxiety the most common mental health condition in Australia. There are different types of depressive disorders, which include:

- Major depression — also known as depressive disorder, clinical depression, unipolar depression or depression. Symptoms include a low mood and a loss of interest or pleasure in usual activities for most days, and lasts for over two weeks. It can be classified as mild, moderate or severe.
- Melancholia is a severe form where the person will move very slowly and has a complete loss of pleasure in almost everything.
- Psychotic depression can include hallucinations, delusions (false beliefs), or paranoia.
- Antenatal and postnatal depression occurs during pregnancy (antenatal) or in the year following childbirth (postnatal). While many women experience the 'baby blues' in the period immediately following childbirth, depression is much longer lasting and can compromise the mother's ability to care for herself, her baby, or other members of her family.

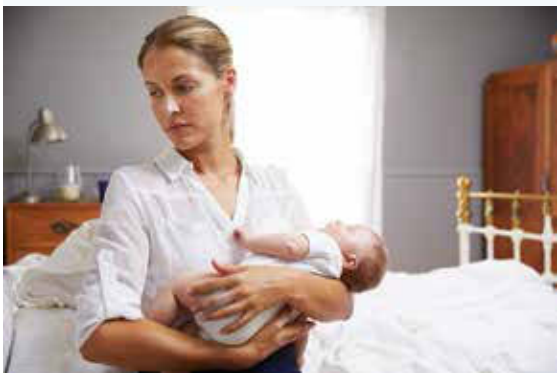

FIGURE 10.15 Postnatal depression affects 16 percent of mothers in the first three months after childbirth

Bipolar disorder

Bipolar disorder is where the individual sufferer has extreme mood swings between **mania** (elevated mood) and depression (feelings of being sad and worthless), usually separated by days or weeks of normal moods. It was previously known as bipolar depression.

When the person is manic, they will typically be full of energy with thoughts and feelings racing. They may talk loudly, function on minimal sleep, lack inhibitions, take large risks and lose their temper easily. People going through a manic episode can find themselves in trouble because they may engage in alcohol and drug consumption, and expensive shopping sprees.

When a person is depressed, their symptoms include feeling sad, worthless, helpless; a withdrawal from social relationships; difficulty in concentrating; diminished interest in pleasurable activities; neglect of appearance; and decreased energy and motivation.

anti-anxiety drugs drugs that aim to inhibit anxiety by restoring the balance of certain chemicals in the brain

anxiety a natural and usually short-lived reaction to a stressful situation; a disorder whereby anxious thoughts, feelings and physical symptoms occur frequently and persistently, disrupting daily life

bipolar disorder a disorder whereby a person has extreme mood swings between mania and depression

mania an elevated mood involving intense elation or irritability

Bipolar disorder is usually experienced by individuals before age 30. Approximately 1.2% of the Australian population is diagnosed with bipolar depression in a lifetime. Bipolar depression occurs equally in males and females and it is more likely to run in families. This suggests that genetic factors may be involved in bipolar disorder. Many people suffering from this disorder are treated using counselling drug therapy.

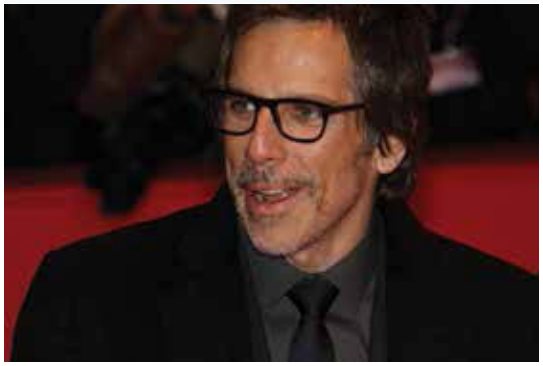

FIGURE 10.16 Ben Stiller suffers from bipolar disorder.

Famous people who have suffered from bipolar depression include Buzz Aldrin (astronaut), Virginia Woolf (author), Francis Ford Coppola (movie director), Axl Rose (singer in Guns N' Roses) and Ben Stiller (actor). After displaying mood swings from aggression to extreme happiness during the making of *Zoolander*, Ben Stiller was quoted as saying 'I have not been an easygoing guy. I think it's called bipolar manic depression. I've got a rich history of that in my family.'

on Resources

assesson Additional automatically marked question sets

10.7 Exercise

learnon

To answer questions online and to receive **immediate feedback** and **sample responses** for every question, go to your learnON title at www.jacplus.com.au.

Select your pathway

LEVEL 1	LEVEL 2	LEVEL 3
Questions 1, 2	Questions 3, 5	Questions 4, 6

Remember and understand

1. What does the word prevalence mean? What is the prevalence of phobias?
2. What are the treatment options for phobias?
3. What is the difference between a fear and a phobia?

Apply and analyse

4. SIS Research the symptoms, prevalence and support available for one of the following disorders. Present your findings in a PowerPoint presentation.
   - Catatonic schizophrenia
   - Post-traumatic stress disorder

Evaluate and create

5. Organise a Mental Health Week in your school to promote acceptance of mental disorders among your schoolmates. You could include activities such as poster presentations about various mental disorders and organise guest speakers to give talks.
6. SIS a. Create a PMI chart on the issue of labelling people with mental disorders.
   b. Form groups of six and compare the charts.
   c. Divide the six students into two groups of three. One group of three is the affirmative side and the other group of three is the negative side.
   d. Develop arguments for or against the topic Labelling people with mental illness is dangerous.
   e. Debate the topic above in front of the class.

Fully worked solutions and sample responses are available in your digital formats.

10.8 Treatment of mental disorders

LEARNING INTENTION

At the end of this subtopic you will be able to describe the treatment of mental health conditions that are used today including psychological therapies, behavioural therapies and biomedical therapies.

10.8.1 Past treatments

One of the earliest explanations of abnormal behaviour related it to supernatural causes. People believed that anyone behaving differently was possessed by the devil or practised witchcraft. The treatment of demonic possession and supernatural behaviour included elaborate prayer rites, forcing the affected to drink terrible tasting concoctions and brews, flogging, drowning and starvation.

In the fourteenth century, people with mental disorders were put into asylums and were chained or tortured. The treatment of mental disorders has greatly changed since then.

Fortunately for mentally ill patients, treatment of mental disorders has changed substantially over time. Originally the mentally ill were housed in large mental asylums, but today patients are placed in home-like surroundings and have the service of physicians who are skilled in the treatment of the conditions

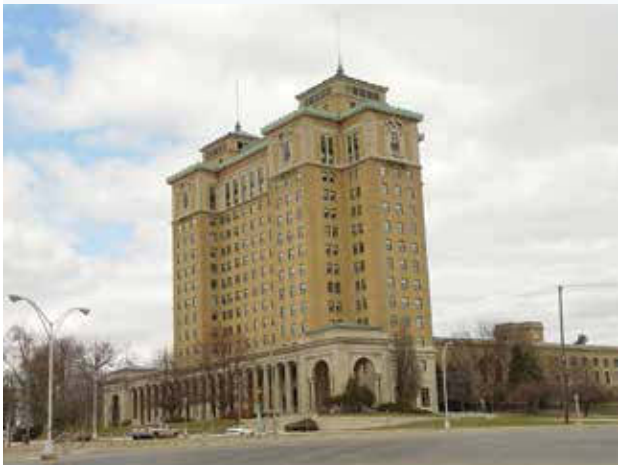

FIGURE 10.17 In the past, people were housed in mental asylums. One famous asylum or sanitarium was Kellogg's Battle Creek Sanitarium, in Michigan. This sanitarium was of the health spa/hospital variety. Kellogg's cornflakes were invented at this institution.

10.8.2 Present treatment of mental disorders

Only acutely ill patients need to be inpatients in psychiatric wards of hospitals. One major reason why patients are able to live among society, rather than being confined to hospitals as was the case in the past, is due to the development of drug treatments. These drugs have allowed patients to be released sooner and cope more effectively within the community.

Today, treatment of mental disorders occurs in two main ways: **psychological therapies,** such as counselling, and **behaviour therapy**; and biomedical therapies, such as drugs and medication. Psychologists tend to specialise in psychological therapies, and doctors and psychiatrists specialise in biomedical therapies.

Psychological therapies

Psychological therapies involve structured interaction (usually verbal) between a professional and a client with a problem.

There are different types of psychological therapies; the most common being cognitive and behavioural therapies.

Cognitive therapies assume that the way we think about things affects our feelings and behaviours. So, if we change what we think about issues that are causing us concern, then we can decrease the concern we are feeling. Cognitive therapists try various methods to teach people more constructive ways of thinking.

psychological therapies structured interaction between a professional and a client to help overcome psychological problems

behaviour therapy a type of therapy that aims to identify and help fix self-destructive or unhealthy behaviours

cognitive therapies types of therapy that aim to teach people more constructive ways of thinking

Instead of trying to alleviate distressing behaviours by resolving a presumed underlying problem, behaviour therapy applies well-established learning principles to eliminate the unwanted behaviour. For example, to treat phobias behaviour therapists replace problem thoughts and maladaptive behaviours with more constructive ways of thinking and acting. This type of therapy is called **systematic desensitisation**.

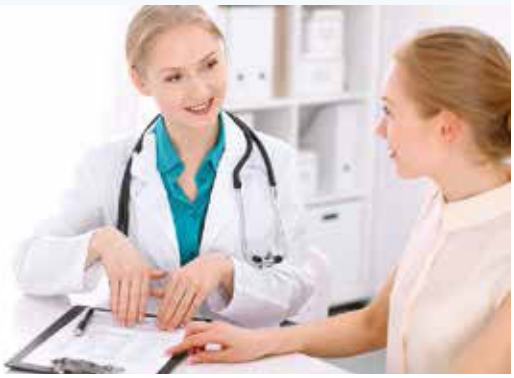

FIGURE 10.18 Counselling of patients may occur in hospitals, clinics or private practices.

Biomedical therapies

Another way of treating mental disorders is by physically changing the brain's functioning — by altering its electrochemical transmissions with drugs.

The most common drugs used to treat mental disorders are **antipsychotic drugs** (to treat schizophrenia), antianxiety drugs (to treat anxiety), and antidepressant drugs (to treat depression).

Along with cognitive and behavioural therapies and medication, the most important treatment for mental illness today is the acceptance and understanding of such illnesses by society. The federal government has implemented a National Mental Health Strategy that aims to:

- promote the mental health of the Australian community
- prevent the development of mental disorders
- reduce the impact of mental disorders on individuals, families and the community
- assure the rights of people with mental illness.

Other campaigns implemented by the government include Beyond Blue, Kids Help Line, Lifeline, and better access to psychiatrists and psychologists through the Medical Benefits Scheme.

systematic desensitisation a type of therapy that aims to desensitise people to their phobias

antipsychotic drugs drugs that treat mental disorders such as depression, anxiety and schizophrenia

on Resources

Weblink Beyond Blue

assessON Additional automatically marked question sets

10.8 Exercise

learnON

To answer questions online and to receive **immediate feedback** and **sample responses** for every question, go to your learnON title at www.jacplus.com.au.

Select your pathway

LEVEL 1	LEVEL 2	LEVEL 3
Questions 1, 2	Questions 3, 4	Questions 5, 6

Remember and understand

1. Describe how people with mental disorders were treated in the past.
2. How are mental disorders treated today?
3. What are the three main types of drugs used to treat mental disorders today?

4. Identify whether the following are characteristics of cognitive therapies or behavioural therapies.

TABLE Characteristics of cognitive or behavioural therapies

Characteristics	Cognitive or behavioural therapies
Teaching people more constructive ways of thinking	
Changing what we think about issues to reduce concern	
Applying established learning principles to eliminate unwanted behaviour	
Using the assumption that the way we think affects our feelings and behaviours	

Apply and analyse

5. How has the development of drugs to treat mental disorders allowed people to live among society, rather than being hospitalised?

Evaluate and create

6. Beyond Blue is a government initiative aimed at educating the community about mental health. Use the Beyond Blue weblink in your Resources section to investigate two ways that the community is educated about mental health in young people. Present your findings in a brochure.

Fully worked solutions and sample responses are available in your digital formats.

10.9 Groups and social psychology

LEARNING INTENTION

At the end of this subtopic you will be able to describe what a group is, why people like to join groups and styles of different group leaders.

10.9.1 What is a group?

We like spending time with others, and feel lonely if we don't. Our social system is structured so that we are members of many different **groups**. We belong to groups such as family, friends, work colleagues, school, sporting teams, religious and community groups. We are also members of groups automatically on the basis of personal characteristics such as sex, age and nationality.

Sociology is the study of social life, social change, and the social causes and consequences of human behaviour. Sociologists investigate the structure of groups, organisations, and societies, and how people interact within these contexts. One construct they closely examine is groups and group behaviour.

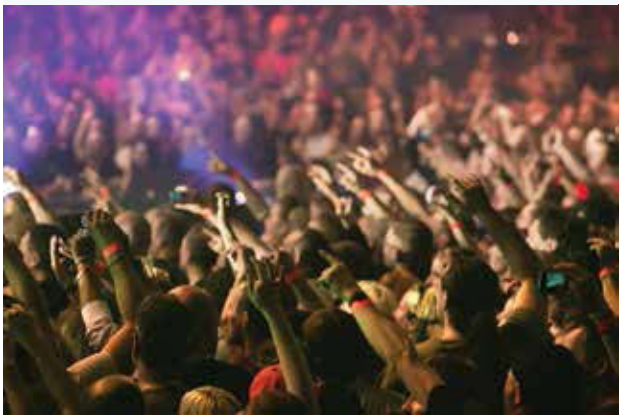

FIGURE 10.19 People in a crowd at a concert do not all interact with each other. Are they a group or a collective?

group collection of two or more people who interact with and influence one another and who share a common purpose

Are two people waiting in line at the supermarket a group? What about the crowd at a concert? According to social psychologists, a group is any collection of two or more people who interact with and influence one another, and who share a common goal or purpose. Therefore, the two people in line at a supermarket are not classified as a group if they do not communicate with each other. Similarly, members of a crowd at a concert do not all communicate with each other, and so are not classified as a group either. However, members of the band they are enjoying are interacting together and are classified as a group. The two former examples are known as a **collective** — an assemblage of people who have minimal contact with each other.

Why do people join groups?

People join groups to meet their social needs and to feel a sense of connectedness or belonging with others. There are other reasons why social connectedness is important to us. One need is the desire to associate and be involved with others. This is known as **affiliation**. Affiliation tells us about other people's attitudes and feelings, and provides us with a source of information to which we can compare our own attitudes and feelings.

Another reason humans join a group is to give a sense of **self-identity**. Self-identity is a personal awareness of ourselves, or knowing where we 'fit in' in society.

People also join groups to perform tasks and attain goals that cannot be achieved as an individual. For example, the captain of a football team cannot win on his own. He needs his team-mates to play the match with him in order to win.

collective a collection of two or more people who do not interact with all other members of the collection

affiliation the human need for involvement and belonging to a social group

self-identity the personal awareness of one's self and where they fit into society

democratic leadership a balanced approach to leadership that allows group members to participate in decision making

laissez-faire leadership a person-oriented approach to leadership style whereby the leaders are friendly and helpful but do not have direct control over the group

10.9.2 Leadership of a group

Within a group, one or more members often carry a higher level of power or status than other members. Status refers to the importance of an individual's position within a group. Leadership involves an individual or group with high power and status directing a group.

Leaders have a very influential role in society. They are often in powerful positions and can significantly affect the beliefs, attitudes and behaviours of the group members. There are three different leadership styles that leaders use to exert their power.

- **Democratic leadership** is balanced between being task-oriented and people-oriented. Democratic leaders encourage all group members to participate in decision-making. They support the opinions of the group and promote cohesiveness, attainment of goals and ownership of decisions. Group members are satisfied because they feel that their opinions are acknowledged by the group. As discussed earlier in this topic, good leaders typically have a high EQ.
- **Laissez-faire leadership** this is a person-oriented leadership style where leaders are friendly and helpful, but have no direct control over the group. Instead, the group members have the control. The leader supports the group and wants them to have a good time — regardless of the outcome. This type of leadership is ineffective as goals are seldom reached, but group members are happy because their opinions are heard.

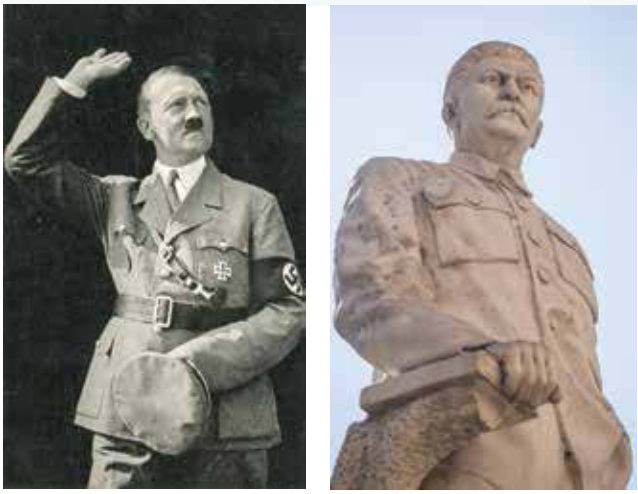

FIGURE 10.20 Hitler (left) and Stalin (right) both employed an autocratic leadership style. They both made many decisions that affected the lives of Europeans and the rest of the world.

- **Autocratic leadership** this is a task-oriented leadership style where the leader makes the decisions for the group and has complete control of them. These leaders emphasise the importance of completing the task through the use of rewards and punishment. Often, individual members are dissatisfied because their opinions have not been heard. People who have employed this type of leadership include Hitler, Stalin and **cult** leaders.

autocratic leadership a leadership style whereby the leader makes all decisions and has complete control

cult a social group defined by intense belief and devotion to unusual religious or spiritual beliefs

CASE STUDY: Cults

A cult is led by an all-powerful and charismatic leader who is seen as the guiding spirit. Members of a cult are devoted to the leader, an idea or object. A cult usually has a religious basis, separates itself from the rest of society, and it may abuse the rights of the members.

A cult controls its members in different ways. These forms of control include: not allowing members to think for themselves apart from the group, allowing them to accept only what they are told, breaking relationships with friends and relatives outside the group and forcing them to unquestioningly submit to the group's teachings and directions — breaking their own free will. This control of members may occur by means of intimidation and the heavy use of guilt.

One of most infamous cults of recent times is Aleph, formerly known as Aum Shinrikyo. Aum Shinrikyo was responsible for a poisonous gas (sarin) attack on the Tokyo subway in 1995, which killed 13 people and injured thousands more. Senior members of the cult responsible for the Toyko gas attack received the death penalty. It is a doomsday cult that predicts the end of human civilisation except for members of the cult. While it has a belief system with elements of Buddhism, Hinduism, Christianity and the writings of Nostradamus, it has been designated a terrorist organisation by many countries. It is currently under surveillance by the Japanese government.

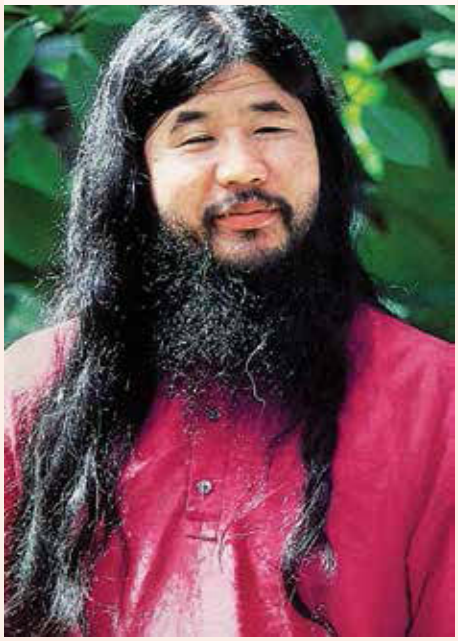

FIGURE 10.21 Shoko Asahara — founder of the Aleph (formerly Aum Shinrikyo) cult

on Resources

eWorkbook The ten best songs, ever! (ewbk-6441)

assesson Additional automatically marked question sets

10.9 Exercise

learnon

To answer questions online and to receive **immediate feedback** and **sample responses** for every question, go to your learnON title at www.jacplus.com.au.

Select your pathway

LEVEL 1	LEVEL 2	LEVEL 3
Questions	Questions	Questions
1, 2, 4	3, 6, 9	5, 7, 8

Remember and understand

1. What is the difference between a group and a collective?
2. What are the three leadership styles?
3. MC Which of the following is least likely to be classified as a group?
   A. A queue of people waiting to enter a concert
   B. Your class at school
   C. People stuck in an elevator for two hours
   D. Six teachers sitting in the staff room talking
4. MC Which of the following is least likely to be classified as a collective?
   A. Spectators at the AFL Grand Final
   B. People in a cinema watching a movie
   C. People stuck in an elevator for two hours
   D. People sitting in a hospital waiting room
5. How do cult leaders exercise their control?

Apply and analyse

6. Think of an example, other than the ones already mentioned, for each leadership style.
7. Explain how belonging to a group, such as a peer or sporting group, may have an important effect on a young person's sense of personal identity.

Evaluate and create

8. Research a cult such as the Manson Family on the internet. Identify how the members were coerced into the group and any other interesting information you can find.
9. SIS Create a PMI chart of the autocratic leadership style.

Fully worked solutions and sample responses are available in your digital formats.

10.10 Forensic psychology

LEARNING INTENTION

At the end of this subtopic you will be able to describe the role of a forensic pathologist in solving crimes and why lie detector tests are not allowed as evidence in Australian courts.

10.10.1 What is forensic psychology?

Do you like watching crime shows on television? These shows demonstrate how evidence is collected and how crimes are solved. The actual collection of evidence is done by scientists, but forensic psychologists also play an important role in the apprehension of perpetrators (catching the person who committed the crime).

Forensic psychology involves applying psychological knowledge and principles to legal issues. Forensic psychology investigates many aspects of crime, such as the reliability of evidence and eye-witness testimony, the role of human memory, decision-making, particular group decision-making (as in juries), and questions of the general credibility of witnesses.

What do forensic psychologists do and where do they work?

The work undertaken by a forensic psychologist is varied and may include: working with the police; building criminal profiles; assessing a criminal's state of mind and whether they are sane or not; assessing whether the person is mentally

forensic psychology the application of psychological knowledge and principles to legal issues

fit to enter a plea (guilty or not) or stand trial; giving advice or an expert opinion to a court; assessing and treating people who are the victims of crime or witnesses of crime; providing treatment to offenders in prison; assessing the **dangerousness** of an offender (that is, whether they are likely to re-offend or not); and conducting research in areas of forensic psychology, such as personality characteristics of stalkers, jury behaviour and so on. Forensic psychologists usually work with the police at jails or in law courts.

Dangerousness

Forensic psychologists may need to determine if a person is dangerous or not. Dangerousness describes the likelihood of a person committing a serious act of violence, with little provocation. Assessing dangerousness means making a prediction about whether the person will be violent in the future.

Criminal profiling

Another role of a forensic psychologist may be to provide a criminal profile of a perpetrator. Criminal profiling is a technique used to assist in the identification and apprehension of a likely offender for a particular crime. A criminal profile is a portrait or picture of a particular offender: the physiological characteristics such as sex, race, body build, height, weight, left or right handedness; psychological characteristics such as intelligence level, personality, aggressiveness; and personal details such as employment status, socio-economic status, marital status, clothing preference, where they live, and car type or preference.

Sometimes when police are investigating the death of someone, they notice that behaviours or clues are similar to a past murder. They are then able to link the murders. Someone who kills multiple people over time is known as a serial killer.

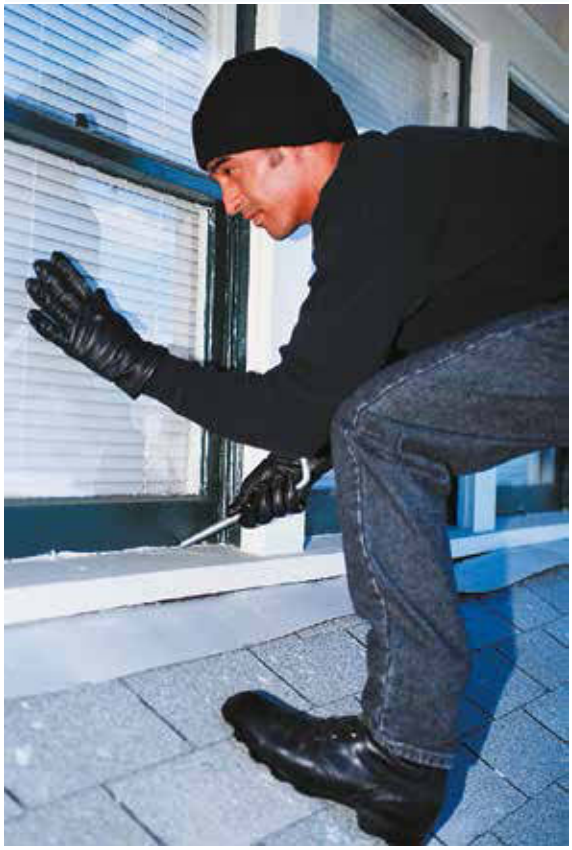

FIGURE 10.22 Forensic psychologists help police create a criminal profile of an offender.

10.10.2 Serial killers

The leading authority on serial killers is the FBI, the United States Federal Bureau of Investigation. The FBI has studied serial killers methodically and has compiled vast amounts of information concerning the killers themselves, their methods, and their motivations on a criminal profiling database.

Personality characteristics that seem to be more common in serial killers, compared to other people, include impulsiveness, low self-esteem, poor social skills, competitive and aggressive behaviour, a lack of remorse and guiltlessness. An inherent sadistic nature is another part of the serial killer psyche, along with a fascination for violence, injury and torture.

dangerousness the likelihood of an offender to commit a serious act of violence with little provocation

10.10.3 The polygraph

In some countries, a polygraph (commonly called a lie detector) is used to determine if an accused person is telling the truth or not. It is often the role of a forensic psychologist to administer the **polygraph**.

People tell lies and deceive others for many reasons. Most often, lying is a defence mechanism used to avoid trouble with the law, a boss or authority figures. Sometimes you can tell when someone is lying, but other times it may not be so easy. Polygraphs are instruments that monitor a person's physiological reactions. These instruments do not, as their nickname suggests, detect lies. They can only detect whether deceptive behaviour is being displayed.

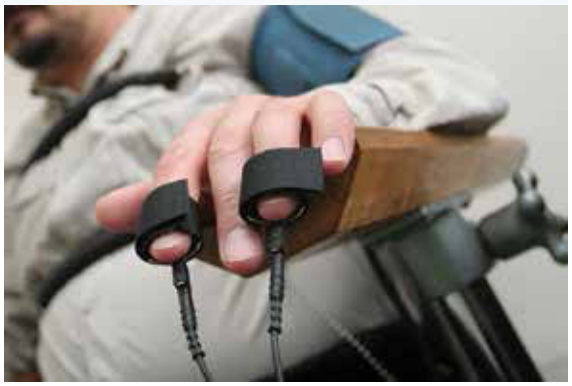

FIGURE 10.23 During a polygraph test, galvanic skin resistance is measured, which reflects the amount of sweat on the skin. The more sweat on the skin, the higher the arousal and the less resistance it has to electrical currents.

A polygraph instrument measures a person's arousal. Arousal refers to how alert or aware someone is of the environment. A person's heart rate, blood pressure, respiratory rate and electrodermal activity (sweatiness, in this case of the fingers) are measured and compared to normal levels. The more aroused someone becomes when asked about a crime, the more likely the person is lying.

Results from the polygraph are not allowed as evidence in Australian courts because it does not measure lies. Other conditions such as nervousness, stress, headaches, muscular problems and even the common cold can cause an increase in a person's arousal. Polygraphs can also be cheated.

polygraph a machine that attempts to detect deceptive behaviour by measuring arousal

CASE STUDY: How to cheat the polygraph test

One way of cheating the polygraph test is by hurting yourself — by stepping on a pin, clenching a muscle very tightly or biting your lip — when asked questions. The experience of pain also increases arousal, so the person operating the polygraph machine may think the person is just a highly anxious person, rather than a lying murderer!

on Resources

assesson Additional automatically marked question sets

10.10 Exercise

learnON

To answer questions online and to receive **immediate feedback** and **sample responses** for every question, go to your learnON title at www.jacplus.com.au.

Select your pathway

LEVEL 1	LEVEL 2	LEVEL 3
Questions	Questions	Questions
1, 2, 3	4, 5	6, 7

Remember and understand

1. Describe the role of a forensic psychologist.
2. What is the difference between a forensic psychologist and a forensic scientist?
3. MC Where do forensic psychologists work?
   - A. In laboratories
   - B. In doctors' clinics and hospitals
   - C. In counselling services
   - D. In jails or in law courts
4. Explain why the polygraph is inadmissible in Australian courts.
5. Decide whether the following are true or false. Justify any false responses.

Statement	True or false?
a. Forensic psychologists collect evidence at the scene of a crime.	
b. Forensic psychologists work with police while developing the criminal profile of a suspect.	
c. The best predictor of dangerousness is a history of violent behaviour towards others.	
d. The polygraph measures lies.	
e. The results of polygraph tests are inadmissible as evidence in a court of law in Australia.	

Apply and analyse

6. Research the role of forensic scientists, including ballistics experts, forensic serologists and forensic entomologists. What are the differences between each of these scientists?

Evaluate and create

7. SIS Create a PMI chart of the use of criminal profiling in the apprehension of perpetrators of crime. Compare your chart with that of the person sitting next to you.

Fully worked solutions and sample responses are available in your digital formats.

10.11 Review

Access your topic review eWorkbooks

Topic review Level 1	Topic review Level 2	Topic review Level 3
ewbk-6443	ewbk-6445	ewbk-6447

on Resources

10.11.1 Summary

Introducing psychology

- Psychology is a branch of science that investigates how our brain influences our thoughts, feelings and behaviours.
- Psychology is a growing science, investigating interesting ideas such as why serial killers kill, why we compete against each other and why stress makes us sick.
- Psychology is the systematic study of thoughts, feelings and behaviours.
- Psychologists can work in many areas, including sport, forensic, health, counselling, clinical, neuropsychology, academic, educational and organisational psychology.

The brain

- The outer layer of the brain, the cerebral cortex, is responsible for: problem solving, memory, personality, judging, planning, learning, logical reasoning and decision making. The cerebral cortex is divided into two halves called cerebral hemispheres.
- The left and right hemispheres have different specialisations but work together.
- The two hemisphere share information through the corpus callosum.

Intelligence

- Psychologists' definitions of intelligence range from 'intelligence is what intelligence measures' to definitions such as 'a psychological potential to solve problems or to fashion products that are valued in at least one cultural context'.

Emotions and communication

- Various types of nonverbal communication are possible, including kinesics (body language) and personal space.
- Stress occurs any time we must change in order to fit in with an environment.
- High emotional intelligence (EQ) allows people to better understand, empathise and negotiate with people. EQ is regarded as more important than IQ for success in life.

Sleep and sleep disorders

- Rapid eye movement sleep (REM sleep) occurs throughout the night. It involves the eyes moving around rapidly (while the eyelids are closed), muscle twitching and irregular breathing. People dream during REM sleep.
- Non-rapid eye movement sleep (NREM sleep) is divided into four stages, from a very light sleep (stage 1) to a very deep sleep (stage 4).
- Sleep problems that disrupt the normal NREM–REM sleep cycle, including the onset of sleep, are called sleep disorders. Most can be successfully treated. Insomnia is one form of sleep disorder.
- Sleep phenomenons are normally occurring behaviours and can include sleep walking, sleep talking, nightmares and night terrors.

Psychopathology

- Symptoms or signs are the characteristics that allow a psychologist to diagnose a mental disorder. A diagnosis involves putting a label on a set of symptoms.

- The word 'prevalence' refers to how common a disorder is within the community.
- A phobia is an intense, irrational fear and avoidance of an activity, a situation or a particular object.
- Bipolar depression is a depressive disorder where the individual sufferer has extreme mood swings between mania (elevated mood) and depression (feelings of being sad and worthless), usually separated by days or weeks of normal moods.

Treatment of mental disorders

- Today, treatment of mental disorders occurs in two main ways: psychological therapies, such as counselling and behaviour therapy; and biomedical therapies, such as drugs and medication.

Groups and social psychology

- In a collective, people do not all interact with each other. In a group, members interact with each other.
- Leadership involves an individual or group with high power and status directing a group.
- Democratic leadership is balanced between being task- and people-oriented.
- Laissez-faire leadership is a person-oriented leadership style where leaders are friendly and helpful but have no direct control over the group. Instead, the group members have the control.
- Autocratic leadership is a task-oriented leadership style where the leader makes the decisions for the group and has complete control of them.

Forensic psychology

- Forensic psychology involves applying psychological knowledge and principles to legal issues.

10.11.2 Key terms

affiliation the human need for involvement and belonging to a social group
anti-anxiety drugs drugs that aim to inhibit anxiety by restoring the balance of certain chemicals in the brain
antipsychotic drugs drugs that treat mental disorders such as depression, anxiety and schizophrenia
anxiety a natural and usually short-lived reaction to a stressful situation; a disorder whereby anxious thoughts, feelings and physical symptoms occur frequently and persistently, disrupting daily life
arousal the state of being physiologically or psychologically activated
autocratic leadership a leadership style whereby the leader makes all decisions and has complete control
behaviour therapy a type of therapy that aims to identify and help fix self-destructive or unhealthy behaviours
bipolar disorder a disorder whereby a person has extreme mood swings between mania and depression
cerebral cortex the outer layer of the brain, which processes information and is linked to memory and problem solving
cerebral hemispheres the two halves of the cerebral cortex, both responsible for different ways of thinking
cognitive therapies types of therapy that aim to teach people more constructive ways of thinking
collective a collection of two or more people who do not interact with all other members of the collection
control group a group of participants within an experiment who are not exposed to the variable being tested, and are used to compare to the experimental group
corpus callosum the part of the brain that connects the two hemispheres, allowing them to function interactively
criminal profiling a profile detailing the physical and behavioural traits of a criminal that is used by detectives and police
cult a social group defined by intense belief and devotion to unusual religious or spiritual beliefs
dangerousness the likelihood of an offender to commit a serious act of violence with little provocation
democratic leadership a balanced approach to leadership that allows group members to participate in decision making
depression lasting and continuous, deeply sad mood or loss of pleasure
emotion a complex pattern of bodily and mental changes
experimental group a group of participants within an experiment who are exposed to the variable being tested
forensic psychology the application of psychological knowledge and principles to legal issues
group collection of two or more people who interact with and influence one another and who share a common purpose
insomnia a sleep disorder whereby a person has difficulty either falling asleep or staying asleep
intelligence has no agreed definition — some definitions include: 'the ability to learn and solve problems' and 'the capacity for logic, understanding, self awareness and creativity'
kinesics the study of body language as a type of non-verbal communication
laissez-faire leadership a person-oriented approach to leadership style whereby the leaders are friendly and helpful but do not have direct control over the group
mania an elevated mood involving intense elation or irritability

non-rapid eye movement sleep (NREM sleep) stages of sleep characterised by the absence of rapid eye movements
personality the combination of characteristics or qualities that form an individual's distinctive character
personal space the space within a small distance of a person
phobia an intense or irrational fear of something that poses little or no threat
polygraph a machine that attempts to detect deceptive behaviour by measuring arousal
population the entire group of people who are being studied from which a sample is selected
prevalence the percentage or proportion of the population that have a certain illness or disorder
pseudosciences fields that are not sciences, despite having scientific sounding names or claiming to be scientific
psychiatrists medical doctors that specialise in the diagnosis and treatment of medical illness
psychological therapies structured interaction between a professional and a client to help overcome psychological problems
psychologists an expert or specialist in psychology
psychology the systematic studies of thoughts, feelings and behaviours
psychopathology the scientific study of mental disorders
rapid eye movement sleep (REM sleep) a stage of sleep characterised by the repetitive, brief and erratic movements of the eyeballs under eyelids
sample a smaller group of individuals selected from a larger group that has been chosen to be studied
schizophrenia a disorder that affects a person's ability to think, feel and behave clearly
scientific method a systematic and logical process of investigation to test hypotheses and answer questions based on data or observations
self-identity the personal awareness of one's self and where they fit into society
sleep disorders problems that disrupt the normal sleep cycle
sleep phenomenon behaviours that occur at night including sleepwalking, sleep talking, nightmares and night terrors
somnambulism another word for sleepwalking
symptoms physical or psychological features of a disease or disorder
systematic desensitisation a type of therapy that aims to desensitise people to their phobias

on Resources

eWorkbooks Study checklist (ewbk-6449)
Literacy builder (ewbk-6450)
Crossword (ewbk-6452)
Word search (ewbk-6454)

Digital document Key terms glossary (doc-35035)

10.11 Exercise

learnON

To answer questions online and to receive **immediate feedback** and **sample responses** for every question, go to your learnON title at www.jacplus.com.au.

Select your pathway

LEVEL 1	LEVEL 2	LEVEL 3
Questions	Questions	Questions
1, 2, 7, 8, 9, 10, 12, 14, 18, 20	3, 4, 6, 11, 13, 16, 22, 23, 25	5, 15, 17, 19, 21, 24, 26

Remember and understand

1. MC Which of the following is NOT a behaviour?
   A. Blinking
   B. Going for a walk
   C. Laughing
   D. Having a toothache

2. **MC** A major difference between a psychologist and a psychiatrist is that:
   A. a psychologist is allowed to perform medical procedures whereas a psychiatrist is not
   B. there are fewer areas of specialisation in psychology than there are in psychiatry
   C. a psychologist is allowed to prescribe certain types of medication, whereas a psychiatrist can prescribe all types of medication
   D. a psychiatrist is allowed to prescribe medication whereas a psychologist is not.
3. a. Psychiatrists spend 6 years on average at university, while psychologists spend 11 years on average. True or false?
   b. Explain the differences in work carried out by psychologists and psychiatrists.
4. Why is astrology considered to be non-scientific?
5. Describe the role of an organisational psychologist.
6. What is the role of the corpus callosum in the brain?
7. **MC** Psychologists use the term personality to refer to an individual's:
   A. temperament, mood and ability to relate to others
   B. distinct mix of changing physical attributes, behaviour and thought patterns
   C. relatively unchanging, unique, psychological characteristics and behaviour patterns
   D. all of the above.
8. **MC** Gardner's theory of multiple intelligences proposes that everybody has:
   A. just one type of intelligence
   B. a combination of two different types of intelligence
   C. all of the intelligences but in different quantities
   D. different types of intelligences, except for identical twins.
9. **MC** In an adult, REM sleep constitutes approximately what percentage of the total time spent asleep?
   A. 20% B. 30% C. 40% D. 50%
10. **MC** _____ is the inability to get enough sleep.
   A. Pseudoinsomnia B. Hypersomnia C. Somnolence D. Insomnia
11. The cerebrum is divided into two halves — the left and the right cerebral hemispheres. These hemispheres have specialised functions.
   a. Name two functions of the left hemisphere.
   b. Name two functions of the right hemisphere.
12. Describe the two main functions of the central nervous system.
13. List two types of non-verbal communication. Give an example of each type.

Apply and analyse

14. **MC** The term dangerousness refers to:
   A. the likelihood of a person committing a serious act of violence
   B. the likelihood of a person stalking another person
   C. whether or not the alleged offender is able to understand what they have been charged with
   D. having a mental disorder or intellectual disability at the time of committing the offence.
15.

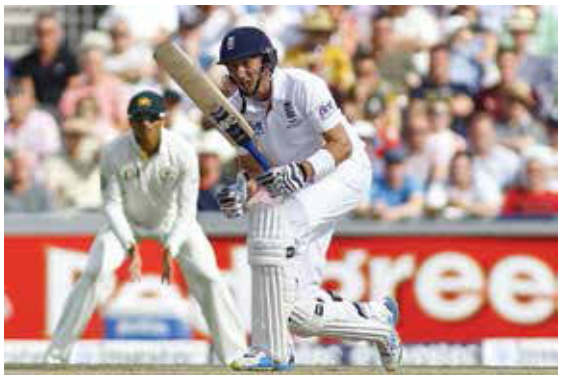

MC Which of the following is least likely to be classified as a collective?
   A. The spectators at a cricket match
   B. The people in a cinema watching a movie
   C. Six people talking at a party
   D. People sitting in a tram

16. **MC** The type of work that may be undertaken by a forensic psychologist could include:
   A. enhancing sporting performance through mental skills training
   B. giving advice or an expert opinion to a court
   C. helping couples to communicate more effectively
   D. assessing an individual's career potential.
17. Which of the multiple intelligences would be important for people working as the following? Explain your response.
   a. Journalist
   b. Ballet dancer
   c. Ecologist

18. MC Forensic psychologists are most likely to be employed by:
    A. schools
    B. large corporate banks
    C. the police
    D. debt-collection agencies.
19. There are four zones of personal space; describe the size and the activities that might occur in the intimate zone.
20. Briefly describe two symptoms of insomnia.
21.

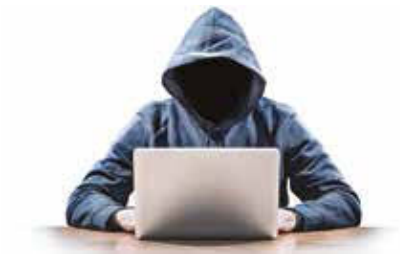

True or false? Justify any false responses.
    a. Multiple murderers who commit crimes over time are called serial killers.
    b. The FBI collects and keeps many criminal profiles in a database that is used to solve other crimes.
    c. One way of cheating the polygraph is to put a pin in your shoe and hurt yourself when answering the irrelevant questions.
    d. The results of a polygraph can be used as evidence in Australian courts.
    e. The polygraph measures lies.

22. Describe how the polygraph works.
23. Describe any other methods of lie detection, besides the polygraph.
24. Investigate the mental disorder, depression. Answer the following questions:
    a. What is the prevalence?
    b. What are the symptoms?
    c. What is the treatment?
    d. What is the relationship between depression and suicide?
    e. How were mental disorders treated pre-nineteenth century?
    f. Name five drugs that are used to treat mental disorders.

Evaluate and create

25. People react differently to different stressful situations. Our interpretations about how well we can cope with a situation affect how well we actually deal with it. However, there are simple methods of reducing a difficult experience into a more manageable experience. These include stress management, relaxation, social support, counselling and aerobic exercise. Research how one of these may be used to reduce stress.
26.

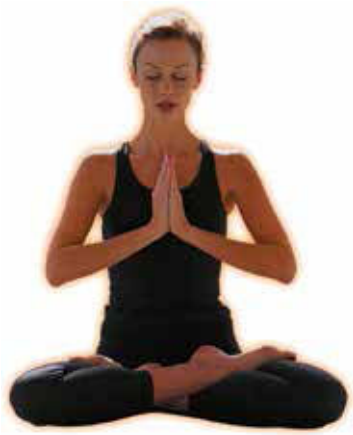

SIS There are many ways of testing intelligence. Use the internet to research two of these methods and create a Venn diagram to display their differences and similarities.

Fully worked solutions and sample responses are available in your digital formats.

on Resources

eWorkbook Reflection (ewbk-3038)

teachon

Test maker
Create customised assessments from our extensive range of questions, including teacher-quarantined questions.
Access the assignments section in learnON to begin creating and assigning assessments to students.

RESOURCE SUMMARY

on Resources

Below is a full list of **rich resources** available online for this topic. These resources are designed to bring ideas to life, to promote deep and lasting learning and to support the different learning needs of each individual.

10.1 Overview

eWorkbooks
- Psychology eWorkbook (ewbk-6424)
- Student learning matrix (ewbk-6426)
- Starter activity (ewbk-6427)

10.2 Introducing psychology

Interactivity
- Gallery: Specialist areas in psychology (int-7051)

10.3 The brain

eWorkbooks
- Labelling parts of the brain (ewbk-6429)
- What are your strengths and weaknesses at school? (ewbk-6433)
- Investigating neurons (ewbk-6431)

Interactivity
- Labelling parts of the brain (int-8133)

10.4 Intelligence

eWorkbooks
- Multiple intelligences (ewbk-6435)
- Types of intelligence (ewbk-6437)

10.5 Emotions and communication

eWorkbook
- Emotions (ewbk-6439)

Interactivity
- Emotional intelligence (int-8134)

10.6 Sleep and sleep disorders

Weblink
- Sleep Health Foundation

10.8 Treatment of mental disorders

Weblink
- Beyond Blue

10.9 Groups and social psychology

eWorkbook
- The ten best songs, ever! (ewbk-6441)

10.11 Review

Digital document
- Key terms glossary (doc-35035)

eWorkbooks
- Topic review Level 1 (ewbk-6443)
- Topic review Level 2 (ewbk-6445)
- Topic review Level 3 (ewbk-6447)
- Study checklist (ewbk-6449)
- Literacy builder (ewbk-6450)
- Crossword (ewbk-6452)
- Word search (ewbk-6454)
- Reflection (ewbk-3038)

To access these online resources, log on to **www.jacplus.com.au**.

11 Forensics

LEARNING SEQUENCE

online only

11.1 Overview
11.2 *The Forensic Herald*
11.3 Who knows who dunnit?
11.4 Forensic toolbox
11.5 Discovering the truth through forensics
11.6 Clues from blood
11.7 Clues in hair, fibres and tracks
11.8 Life as a forensic scientist
11.9 Forensics and the future
11.10 Review

11.1 Overview

Numerous **videos** and **interactivities** are embedded just where you need them, at the point of learning, in your learnON title at www.jacplus.com.au. They will help you to learn the content and concepts covered in this topic.

11.1.1 Introduction

Forensic ballistic investigators use the unique bullet grooves created by individual guns to make a match between bullets and guns. They look at the indentations in cartridge cases and identify them with the chamber marks in the gun they came from. If there is no suspect bullet or gun evidence, the entry point of a bullet hole can be analysed to determine the type and size of the gun, at what angle it was shot, and the minimum and maximum firing distance. Exit bullet holes are often larger than the bullet and can also give clues as to the type of gun used. Residue found in and around bullet holes is generally made up of gunpowder, lead, smoke and unburned particles. The clothing or material through which the bullet passed is handed over to investigators for analysis. It is microscopically examined and chemically processed to determine if there is a pattern of gunshot residue, which provides information on the order, distance and angle of the shots. All this may lead to a conviction!

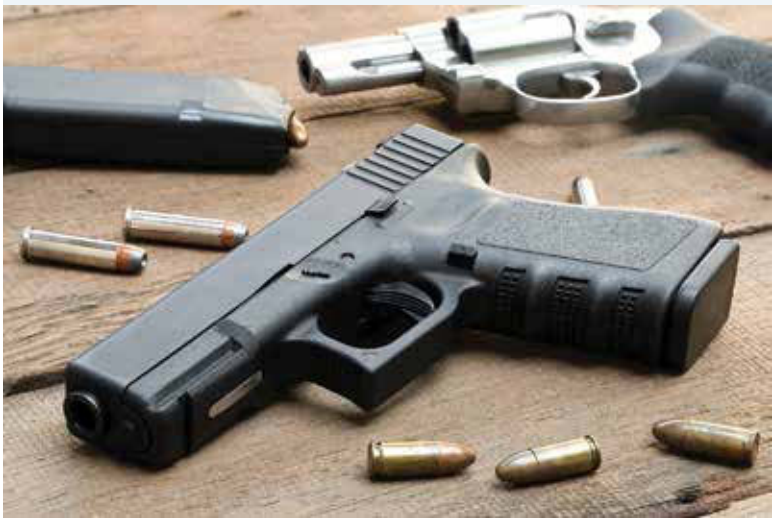

FIGURE 11.1 Different guns create different bullet grooves that can be used as evidence.

on Resources

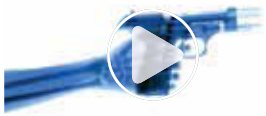

Video eLesson How a gun fires bullets in slow motion (eles-4218)

Watch this video to observe how bullets are fired by a specific type of handgun, observing how the bullet casings fly out. These can help provide evidence at crime scenes.

11.1.2 Think about forensics

1. If there is no body and no gun at a crime scene, what evidence remains to give clues about what happened?
2. What information can be found on a bullet?
3. How do police solve crimes with identical twins when they have the same DNA?
4. Some individuals are born with adermatoglyphia, in which they are born without fingerprints. Would these people be able to commit the perfect crime?
5. In a robbery, other than DNA evidence, what else might a forensics team search for?
6. How much DNA do you need to create a DNA profile?
7. Should the DNA and fingerprints of all individuals be kept in a database?
8. What is the chance you could be incorrectly convicted of a crime?
9. How might broken glass be important in solving a crime?
10. Why are some crimes unsolved despite all the advances in forensics?

11.1.3 Science inquiry

elog-0723

INVESTIGATION F.1

Recreating a crime scene

Aim

To recreate a crime scene and show some of the expected evidence that would allow the crime to be solved

Materials

- a large box or container
- equipment to create a crime scene including different fabrics, pieces of plastic (or rounded glass), cling wrap, cellophane and markers
- scissors
- sticky tape

Method

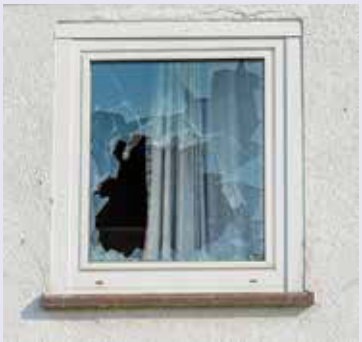

1. Read the excerpt below outlining a crime that has occurred:
   The victim was travelling down her street at 8:00 pm after a dinner with friends. It seemed the local hoons had been out and about, as there were skid marks on the road that were not there 2 hours earlier. Arriving home, the victim unlocked her front door, nothing amiss except a faint smell of cigarette smoke. Upon walking to her bedroom, she noticed that the window had been smashed, creating jagged edges and glass everywhere. Immediately she called the police, who asked if anything was missing. She went to her jewellery box, noticing her engagement ring was gone from its location, hidden away as it no longer fit. The police arrived at the scene and searched for clues as to who the perpetrator may have been.
2. Using the materials provided, create a diorama of the crime scene, including some of the evidence that may have been found at the scene. Use the information in the story and your imagination to help construct this.

Results

Draw a sketch or take a photo of your model. Label the different evidence at the crime scene.

Discussion

1. Summarise the evidence that may be used by the police for a conviction and explain why you placed each piece of evidence in the location you did.
2. Why would it be important for a forensics team to wear protective clothes while examining the scene?
3. How might the police use the evidence to determine who committed the crime?
4. How would police determine if there was only one person involved or multiple?
5. What features outside the house might be useful to help solve this crime?
6. From a search of the evidence, it seemed the thief only opened the jewellery box that contained the ring. What might this suggest?

Conclusion

Summarise how evidence is used by forensics teams to solve crimes such as robberies.

on Resources

eWorkbooks	Forensics eWorkbook (ewbk-6494) Student learning matrix (ewbk-6527) Starter activity (ewbk-6528)
Practical investigation eLogbook	Forensics Practical investigation eLogbook (elog-0735) Access and answer an online Pre-test and receive **immediate corrective feedback** and **fully worked solutions** for all questions.

learn on

11.2 *The Forensic Herald*

LEARNING INTENTION

At the end of this subtopic you will be able to explain how crime scenes are investigated and provide examples of evidence that can be found.

11.2.1 A report from *The Forensic Herald*

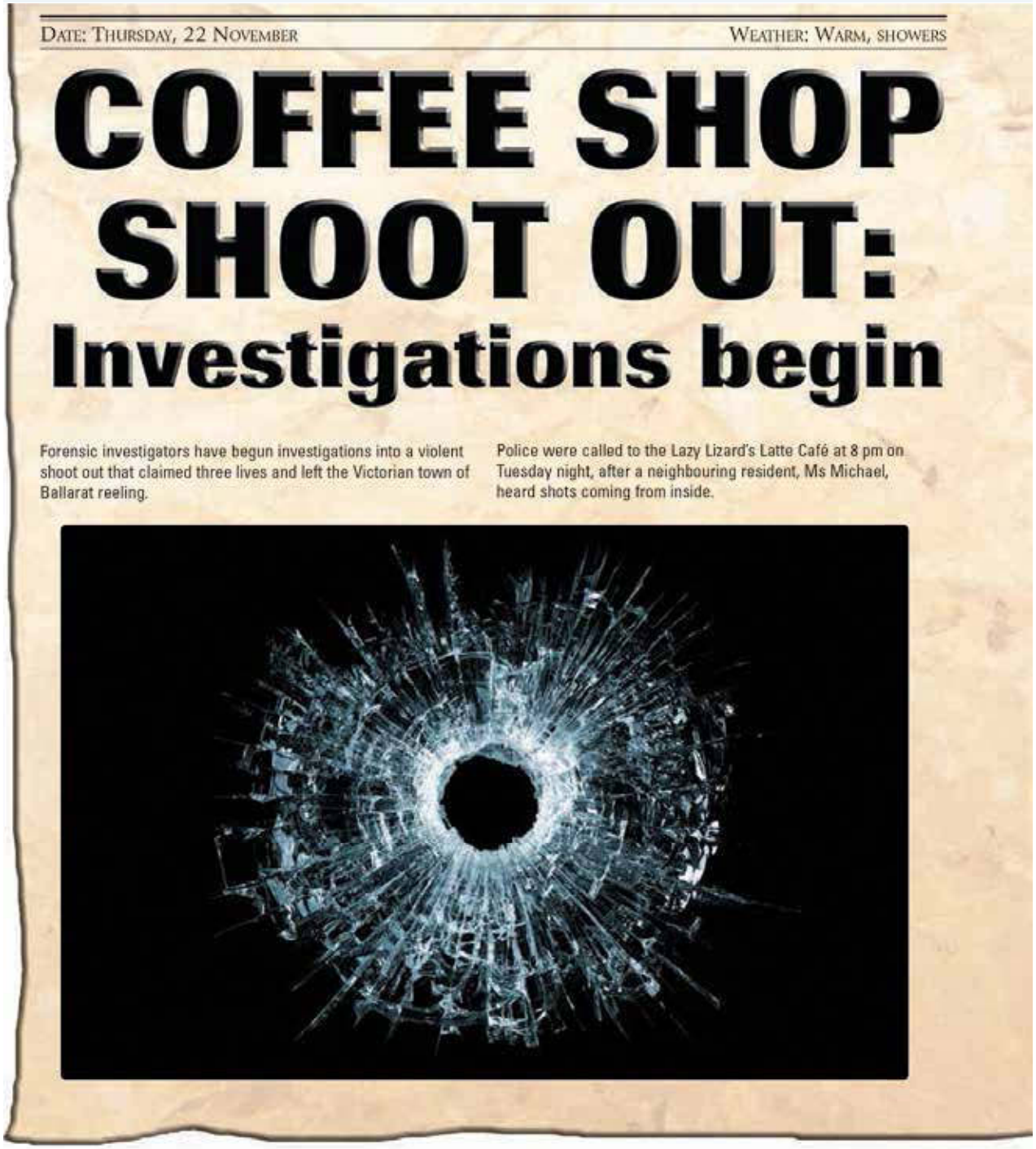

FIGURE 11.2 Shots exploded from the Lazy Lizard's Latte Café today, shattering the quiet streets of Ballarat.

DATE: THURSDAY, 22 NOVEMBER WEATHER: WARM, SHOWERS

COFFEE SHOP SHOOT OUT: Investigations begin

Forensic investigators have begun investigations into a violent shoot out that claimed three lives and left the Victorian town of Ballarat reeling.

Police were called to the Lazy Lizard's Latte Café at 8 pm on Tuesday night, after a neighbouring resident, Ms Michael, heard shots coming from inside.

Sergeant Hurst gave a candid account of the scene, describing it as one of upheaval upon arrival.

'We found the three deceased people, a waitress and two patrons, all bound together with rope, behind the counter of the café. Each had been shot once. And we found traces of blood leading all the way out the door, and tyre marks in the street. So far eight bullet holes in the walls and two through the window have been identified, and investigators are searching for shells and casings as we speak. It was very eerie being the first person there because everything was very still and quiet, except for the ceiling fan that was blowing receipts all over the place, and a burning coffee pot.'

The entire street has been sealed off while investigators collect evidence, a process that could take another day.

'I can confirm that all of the deceased are known to have police records, and at this stage it seems the attack was a robbery as the cash register was found empty. We have no witnesses other than the neighbour who called us. She said that she heard at least six shots,' said Sergeant Hurst.

Blockades have been established at all the main roads leading out of Ballarat, and extra patrol cars are on the beat. Residents are urged to be aware of anyone acting suspiciously and to notify police about any possible information regarding the attack.

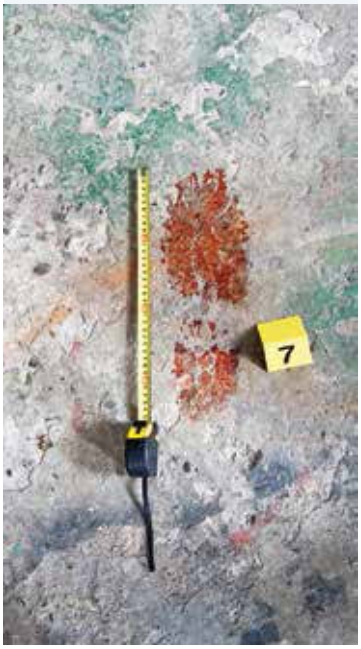

FIGURE 11.3 Evidence left at the crime scene, showing a bloody footprint

ACTIVITY: Map of the crime scene

In groups, brainstorm what you think happened at the Lazy Lizard's Latte Café and present your three key ideas to the class. Create an annotated map of the crime scene that includes the café, street and the possible location of evidence.

on Resources

eWorkbook How observant are you? (ewbk-6496)

assesson Additional automatically marked question sets

11.2 Exercise

learnon

To answer questions online and to receive **immediate feedback** and **sample responses** for every question, go to your learnON title at www.jacplus.com.au.

Select your pathway

LEVEL 1	LEVEL 2	LEVEL 3
Questions	Questions	Questions
1, 3, 8, 10	2, 5, 7, 9	4, 6, 11

Use the report from *The Forensic Herald*, and the details in this subtopic to answer the following questions.

Remember and understand

1. How many bullet holes have been found so far? Why do you think this is significant?

Apply and analyse

2. What evidence is there that indicates at least one other person was in the café at the time?
3. What evidence is there that could indicate the amount of time that passed during and after the attack?
4. Write down all the factors in this story that you think could be clues. Explain why they might be useful.
5. Match the following evidence that could be gathered from a scene with the information that could be found from it.

Evidence	Information
a. Blood traces	**A.** Fingerprints, lip prints, DNA
b. Tyre marks	**B.** Location of shooter, gun type
c. Bullet holes	**C.** Trace where it was purchased
d. Rope	**D.** Car types, direction
e. Café glasses, crockery and cutlery	**E.** Movement of the killer, DNA, blood type

6. What lead would you follow up first? Why?
7. What physical and mental traits do you think the perpetrator would need to carry out this crime?
8. What sorts of questions would you ask the neighbours during your investigations?
9. If all the victims have criminal records, what type of information do you think police will already have on them?
10. Explain why the entire street was sealed off during the collection of evidence.

Evaluate and create

11. SIS Write up a one-page report on your initial conclusions of what happened at the Lazy Lizard's Latte Café.

Fully worked solutions and sample responses are available on your digital formats.

11.3 Who knows who dunnit?

LEARNING INTENTION

At the end of this subtopic you will be able to identify different individuals involved in forensics and understand the difference between medical forensic scientists and forensic field scientists.

11.3.1 Forensic scientists

In Australia, there are two types of forensic investigators: police officers who are trained to collect certain **evidence** at a crime scene, for example, fingerprint and ballistics experts and photographers; and there are forensic scientists. Forensic investigators study the objects or evidence, and provide an expert opinion that can then be used in court.

Forensic scientists are usually university-trained professionals who work in their field of specialty and lend their skills to legal investigations. Forensic science is not a specific branch of science, but a general term for the many disciplines used in crime scene investigation.

evidence facts or information that can be examined to determine whether a proposition is true

The administration of forensic science is the responsibility of each state and territory. In smaller regions, where fewer police work at the stations, they carry out more forensic investigations themselves, while in larger areas such as cities, there are more staff who specialise in different fields. Most forensic scientists work in a number of laboratory, medical and field science situations.

11.3.2 Medical forensic scientists

Forensic biologist

Forensic **biologists** look at the **genetics** of those involved in a crime (figure 11.7). They look at blood types and conduct **DNA** profiling to identify people at the scene of a crime, and to match **suspects** to evidence.

Forensic chemist

Forensic **chemists** will be asked to analyse any substances found at the scene of a crime. They may be asked to establish exactly what a substance is, for example, what type of explosive has been used. If police suspect poisoning, they will call a toxicologist, a chemist who specialises in poisons, to determine what type of drug has been seized, or what poisonous residue has been found, in a coffee cup, for instance.

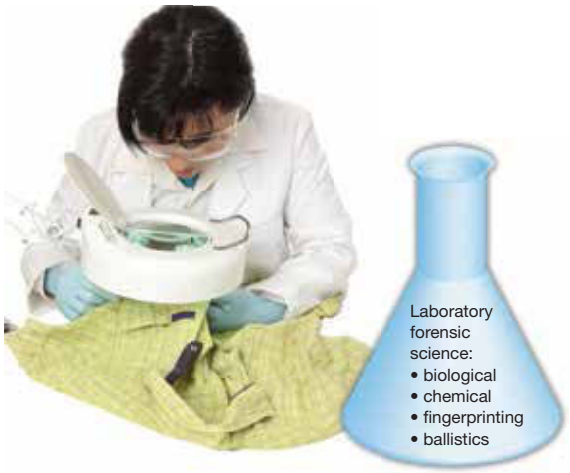

FIGURE 11.4 Examining DNA and blood up close is important in forensics.

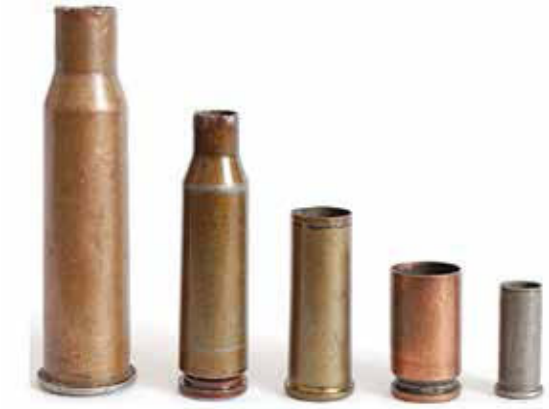

FIGURE 11.5 Some widely different bullet casings from a database of bullets found at a crime scene.

Forensic odontology

Also known as forensic dentistry, these investigators study the dental evidence found at a crime scene and help identify unknown corpses (figure 11.6). Dental enamel is the hardest substance in the body so is often well preserved and can be compared to dental records. Clues can be provided as to the age and identity of a victim by comparing dental evidence to x-rays, dental casts and photographs. Forensic **odontologists** are called to the scene of mass casualties. They can also provide an assessment of bite-mark injuries.

Forensic pathologist

These investigators are licensed **pathologists** in charge of examining bodies to determine things such as the cause of death, wounds and injuries. It is the forensic pathologist who carries out the postmortem — a medical examination of dead bodies, to determine how a person died.

Forensic anthropologist

These specialists help identify bodies that are decomposed, burned or otherwise unrecognisable. They often work in criminal cases where there are only skeletal remains. By analysing the age of the bones and the marks on them, they can help establish the time of death, and the types of wounds sustained by a victim. Forensic **anthropologists** are often called upon to identify victims of mass disasters.

biologists scientists who study the science of life

genetics the study of genes

DNA a substance found in all living things that contains genetic information

suspects people who are thought to be guilty of a crime

chemists scientists who study the atoms and molecules that make up all substances

odontologists scientists who study the structure and diseases of teeth

pathologists people who study the causes and effects of diseases, examining samples for diagnostic or forensic purposes

anthropologists people who are experts in humans and human remains

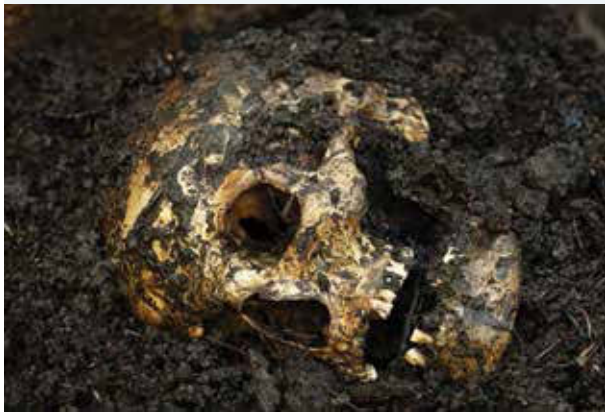

FIGURE 11.6 A skull found at a crime scene can be identified using dental records.

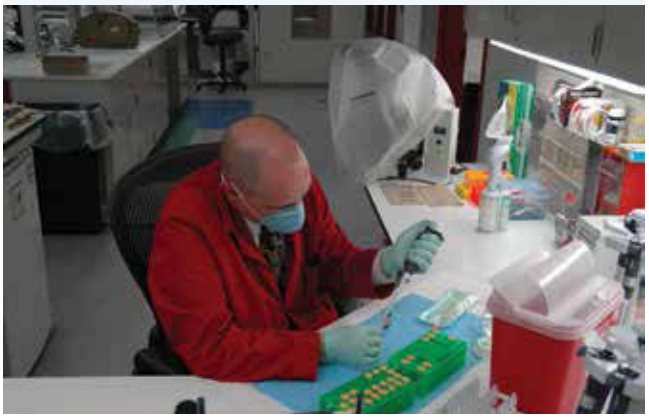

FIGURE 11.7 This forensic scientist processes evidence in a laboratory equipped for DNA extraction.

Forensic psychiatrist

Forensic **psychiatrists** are medically trained doctors. They evaluate a person's mental state, both at the time of an offence and during their trial. They can also be called on to give their opinion about a psychological issue; are involved in caring for prisoners, particularly mentally ill offenders; and provide psychological profiles of unknown perpetrators.

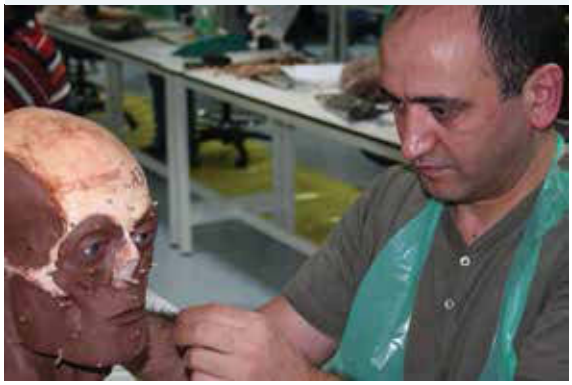

FIGURE 11.8 The facial reconstruction of a victim is built up from a plaster cast of the victim's skull. This is then covered in clay to simulate the facial muscles.

Forensic psychologist

Forensic psychologists are not medical doctors, but are trained in **psychology**. They perform counselling and therapy for problems relating to depression, relationship breakdown and grief, for instance. They also assist in cases such as child custody disputes and child abuse. Like forensic psychiatrists, they can advise judges on the state of defendants and victims' mental health, and provide criminal profiles. They can give their opinions on **civil court** law cases such as workers' **compensation** and wrongful death suits, as well.

11.3.3 Forensic field scientists

Computer forensics

This is the investigation of home computers, office workstations, CDs and laptops. Investigators look at the data storage and processing equipment to determine if it has been used for illegal or unusual activities.

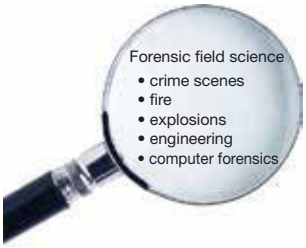

FIGURE 11.9 The role of a forensic field scientist

Forensic botanist

Botanists can use their knowledge to investigate evidence such as plants, seeds and soil to place a suspect at the scene of a crime. For example, soil from a different location could be found in a boot print at the scene. A pollen grain might be found within this soil that can then be traced back to a plant from a suspect's garden.

psychiatrists psychologists that are also qualified medical doctors

psychology the systematic study of thoughts, feelings and behaviours

civil court a court that handles legal disputes, not crimes

compensation money that is awarded to someone in recognition of loss or injury

botanists scientists who study the life of plants

Forensic engineering

This type of investigation is generally carried out for civil cases. Engineers look at materials and structures that do not operate properly. Most **engineering** disasters such as train derailments and aircraft accidents are subject to forensic investigation. For example, forensic engineers were involved at the start of 2020 when a Sydney–Melbourne train derailed at Wallan, leading to the death of the two drivers. Insurance companies also use forensic engineers to investigate **liability**. Appliances, industrial machinery and basic tools can all be investigated if they cause injury or property damage.

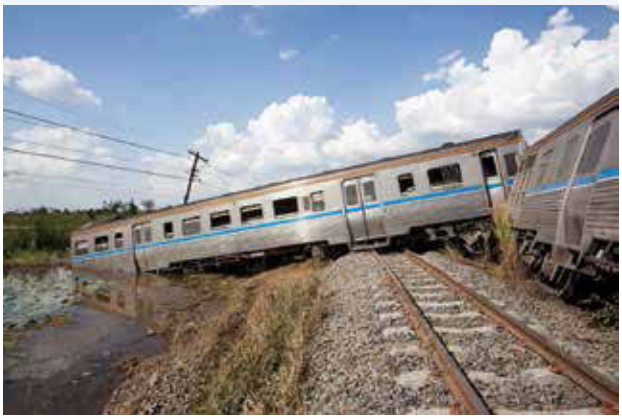

FIGURE 11.10 Forensic engineers explore disasters such as train derailments.

Forensic entomology

A forensic **entomologist** studies the life cycles of insects such as flies, which feed on corpses, to determine the approximate time of death. An entomologist can also determine whether a body has been moved to a different location, based on the types of insects found at the scene.

Flies are attracted to carrion such as human corpses. Different species of fly lay their eggs at different times and their larvae feed on different tissues. By studying the insect population of a corpse and the number and type of insects found on a body, as well as their stage of development, the time of death can be determined.

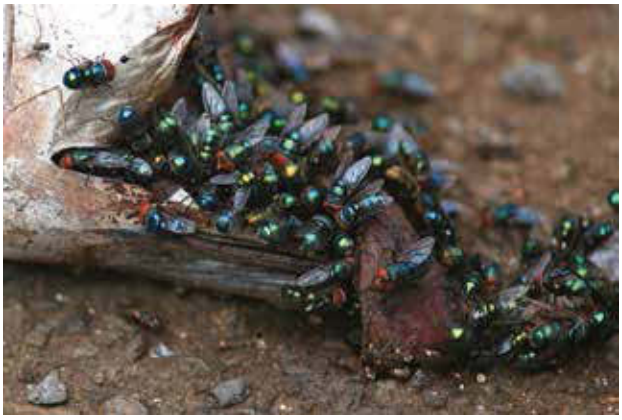

FIGURE 11.11 The population of insects in a corpse can be studied to determine the time of death.

CASE STUDY: Entomology at work

In 2000, Australian entomologist Dr James Wallman was called on to investigate the body of an African man found in a shipping container in Adelaide. Investigators worked out that the container originated on the east coast of Africa and travelled from Dar es Salaam, in Tanzania, to Durban and then on to Fremantle by ship. It was taken to Adelaide by train. The man had apparently tried to hitch a ride down the coast of Africa, but was trapped and died of dehydration, having only a small bottle of water with him. Dr Wallman found three species of African flies on the man's body, and inspected their stages of development. The indications were that a blowfly infestation occurred when the shipping container was near Durban, and that the death probably took place en route between Durban and Dar es Salaam.

engineering the field of science and technology that applies scientific principles to design and build structures

liability an obligation, responsibility, hindrance or something that causes a disadvantage

entomologist a person who studies insects

DISCUSSION

In small groups, discuss the pros and cons of each type of job involved in forensics. Of the different jobs in forensics, discuss in a group which job you would be most interested in and why.

on Resources

eWorkbook Forensic scientists (ewbk-6498)

assesson Additional automatically marked question sets

11.3 Exercise

learnon

To answer questions online and to receive **immediate feedback** and **sample responses** for every question, go to your learnON title at www.jacplus.com.au.

Select your pathway

LEVEL 1	LEVEL 2	LEVEL 3
Questions	Questions	Questions
1, 3, 4	2, 6, 8	5, 7, 9, 10

Remember and understand

1. MC What is a postmortem?
   A. A forensic pathologist
   B. The cause of death
   C. An examination of a witness
   D. An examination of a dead body
2. Name the two broad groups of forensic scientists.
3. Complete the following sentence by filling the gaps with the terms entomologists and botanists.
   _____ investigate plants, seed and soil, whereas _____ examine the life cycles of insects.
4. MC Which of the following forensic scientists examine dental evidence to identify victims?
   A. Entomologists
   B. Biologists
   C. Pathologists
   D. Odontologists

Apply and analyse

5. You have found traces of white powder in a wine glass at a crime scene. Who would you ask to analyse it, and what do you want to know about it?
6. What clues would the soil found on the bottom of a suspect's shoe give?
7. How can environmental factors, such as the weather or scavengers, affect the rate of decomposition of a corpse?

Evaluate and create

8. Create a Venn diagram comparing forensic psychologists and forensic psychiatrists.
9. SIS Research the work of a forensic scientist and find out about one of the cases they have been involved in. Write a report of this case, trying to ensure both qualitative and quantitative data is included.
10. SIS Research the average salary of all the different types of forensic scientists and create a bar graph to display this data.

Fully worked solutions and sample responses are available on your digital formats.

11.4 Forensic toolbox

LEARNING INTENTION

At the end of this subtopic you will be able to describe the different tools used in forensics and be able to understand how fingerprints are used in forensic investigations.

11.4.1 The old-school forensic toolbox

'Those were desperate times for policemen in a hostile country with unpaved streets and uneven sidewalks, sometimes miles from the police station, with little prospects of assistance in case of need ... It took nerve to be a policeman in those days.' So reported Chief Francis O'Neill of the Chicago Police Department in 1903.

A typical forensic toolbox used by crime scene investigators 100 years ago was very basic compared to those used today. Although many of the basic techniques and principles remain the same, modern technology has enhanced the efficiency and accessibility of equipment. However, human observation and intuition are still the most important tools in forensic science.

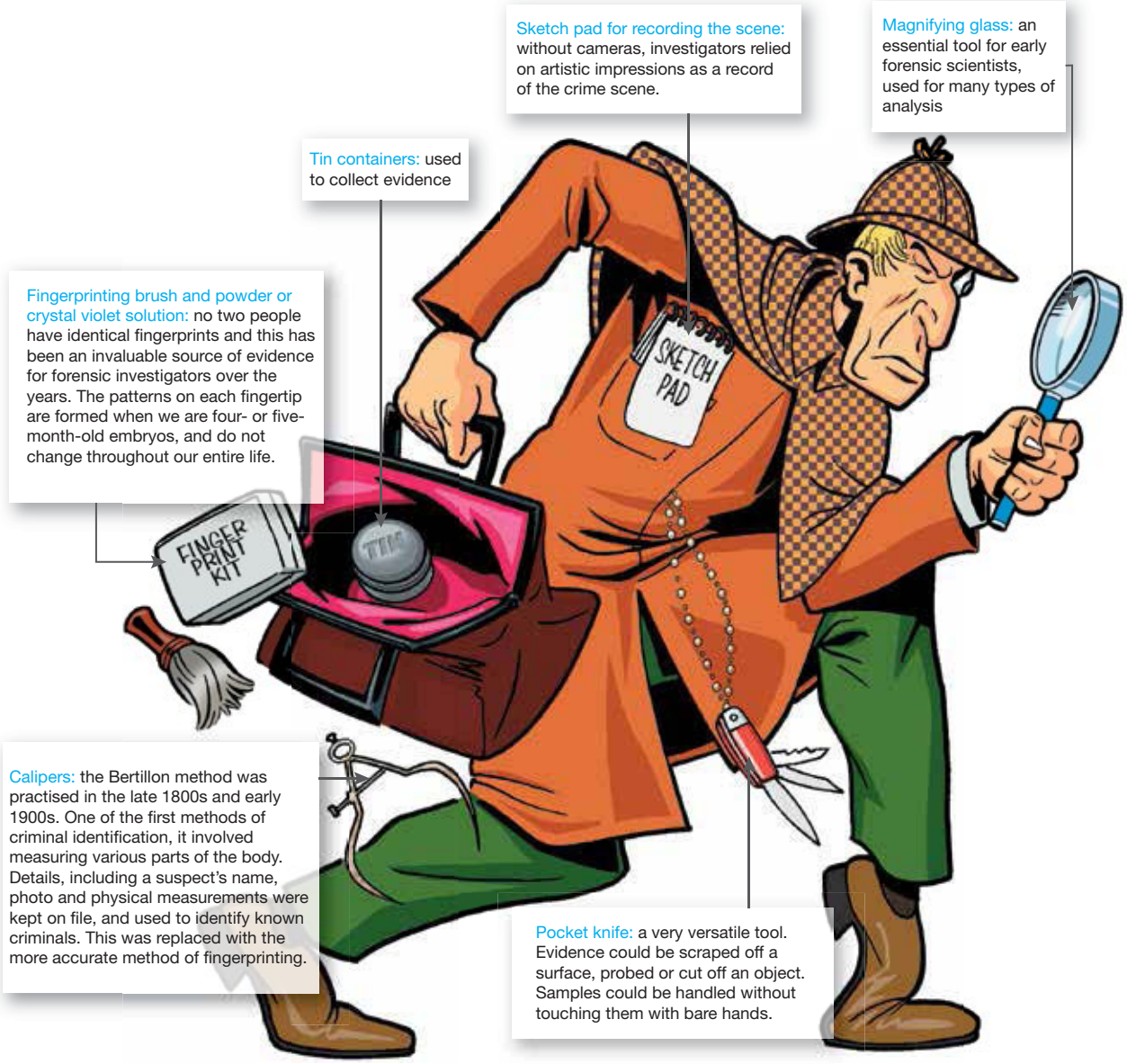

FIGURE 11.12 The old-school forensic toolbox is very different from what is currently used.

11.4.2 Analysing fingerprints

Every fingerprint is unique, formed by various friction ridges on the surface of fingers. The examination of fingerprints is known as dactyloscopy.

While the purpose of fingerprints is not well known, they provide vital clues in crime scenes, and have been used to help solve crimes throughout history. Crimes were solved using fingerprints starting in the late 1800s, but the uniqueness of fingerprints have been understood for an even longer period, with fingerprints used to authenticate government documents and contracts in ancient times.

There are two main types of fingerprint evidence that can be found in crime scenes:

- **Patent fingerprints** (or visible prints) are the easiest to see, often caused by visible substances such as blood or ink. An example of a patent fingerprint is shown in figure 11.13a.
- **Latent fingerprints** are invisible to the human eye and often caused by sweat and oil on the surface of the finger. These are the prints in forensic investigations that are often seen by dusting powder or chemicals over them to gain the print. An example of a latent fingerprint is shown in figure 11.13b.

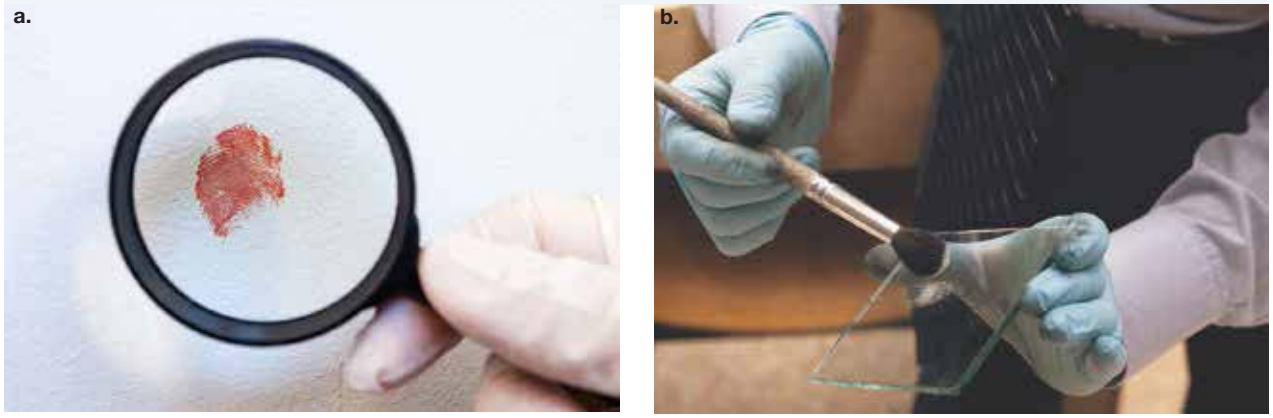

FIGURE 11.13 a. Patent fingerprints and **b.** latent fingerprints

- Other fingerprints, such as plastic fingerprints (fingerprints embedded into a surface as a 3D impression, such as pushing fingers into a bar of soap or wax), may also be found at a crime scene.

While full fingerprints are ideal and provide a richer amount of evidence, often fingerprints at crime scenes are **partial prints**. Partial prints are a small and incomplete section of a full fingerprint. However, these can still be used in crime scenes and forensics.

patent fingerprints fingerprints that leave a visible mark on a surface

latent fingerprints fingerprints that are invisible to the human eye

partial prints a small and incomplete section of a full fingerprint

Identifying fingerprints

One of the earliest ways to explore fingerprints was through the examination of three main patterns: arches, loops and whorls. Sometimes, a composite of these may also be seen. These are shown in figure 11.14.

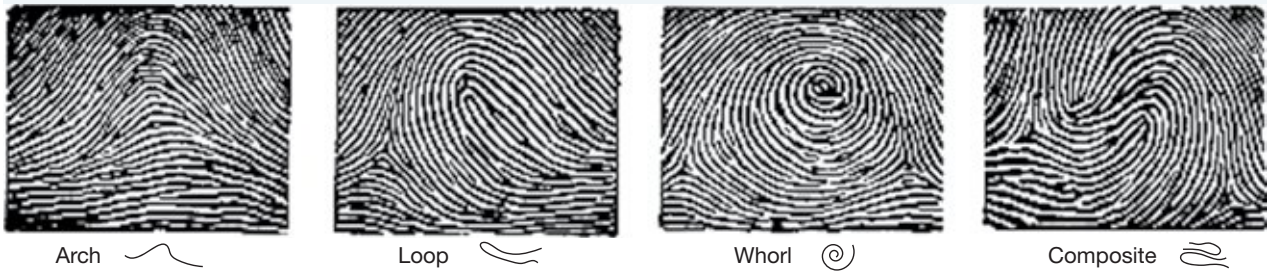

FIGURE 11.14 Different patterns seen within fingerprints

Loops are the most common feature seen in fingerprints, found in over 60% of all fingerprints. Whorls are the next most common feature seen, followed by arches and composites. Other patterns such a double loops and single loops may also be seen. Other unique irregularities (referred to as Galton's details) may also appear in fingerprints. This furthers the unique nature of fingerprints between individuals (and between each finger).

When collecting fingerprints from individuals, two types of methods are used: rolled fingerprints (through rolling the finger from one side to the other, as shown in figure 11.15b), and flat fingerprints. Both of these are usually taken to better verify the prints and ensure accuracy.

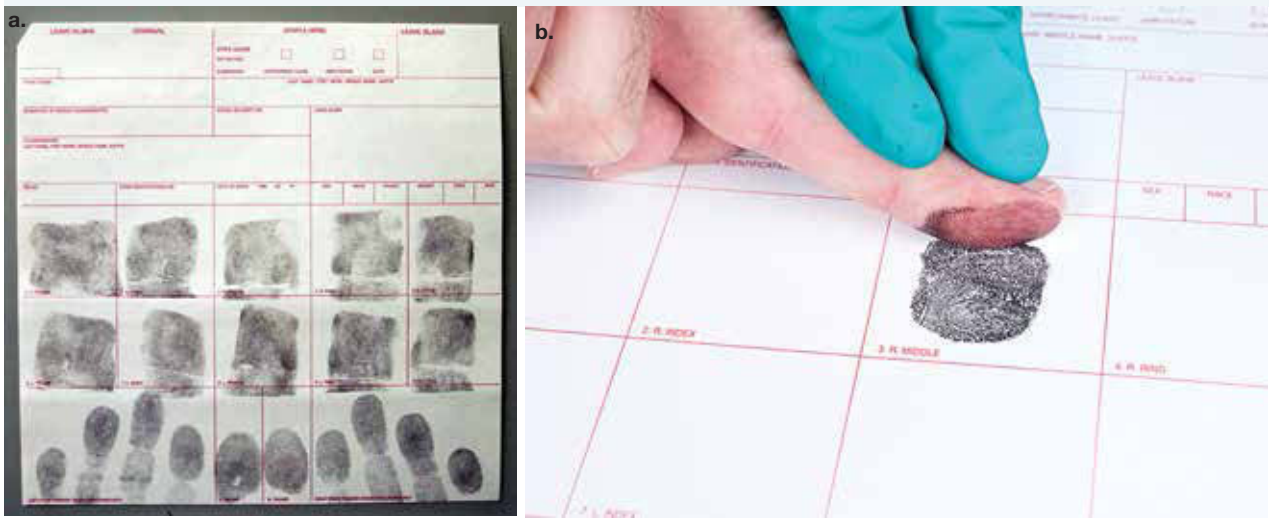

FIGURE 11.15 **a.** Both rolled and flat fingerprints are taken in crime investigations. **b.** An individual providing a rolled fingerprint

While fingerprints used to be checked manually, databases are now used to help find matching fingerprints more rapidly. An example of this is a database such as the Automated Fingerprint Identification System.

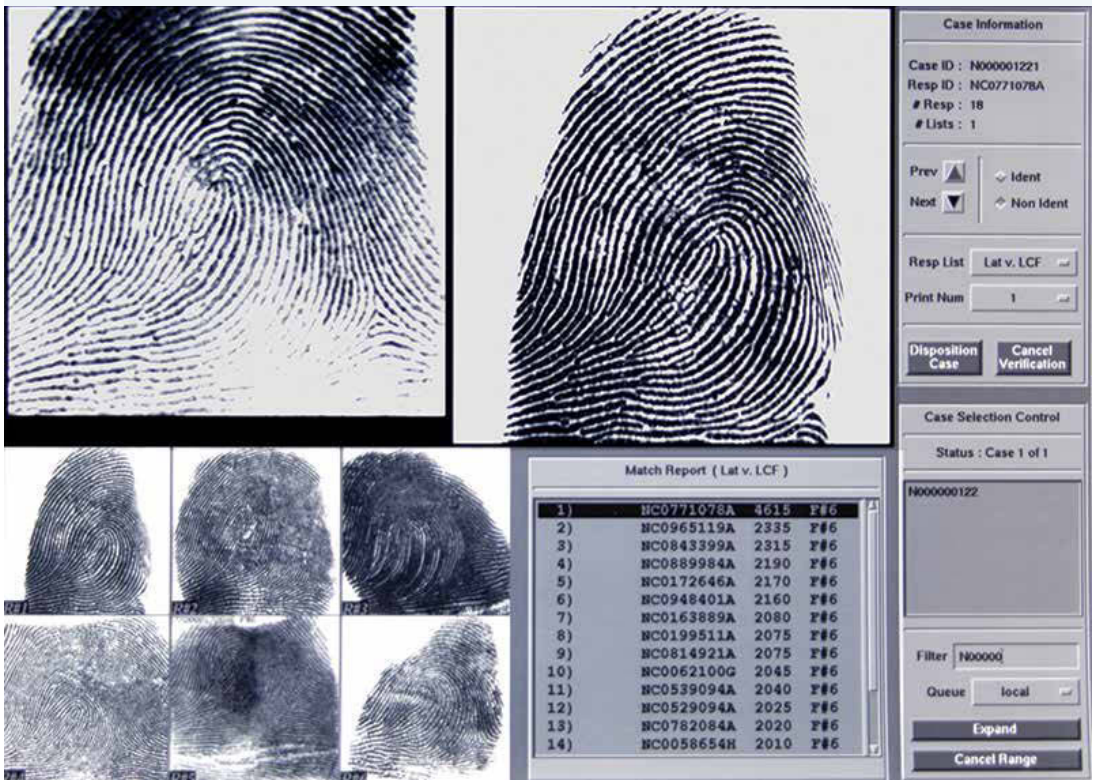

FIGURE 11.16 The Automated Fingerprint Identification System

elog-0723

INVESTIGATION F.2

Are you a loop, arch, whorl or composite?

Aim

To compare different fingerprint patterns

Materials

- an ink pad (black or blue)
- paper
- magnifying glass
- soap
- towel

Method

1. On the left side of the paper write *Left*, and on the right side, write *Right*.
2. Press all your fingers across the ink pad and then place the left-hand fingers on the left half of the page (ensure you use the full pads, not just the fingertips), beginning with the thumb and then the fingers.
3. Then do the same with the right hand on the right side of the paper.
4. After cleaning your hands, label each print: thumb, index finger, middle finger, ring finger and little finger.
5. You may wish to also do rolling fingerprints for each of your fingers and compare the results.

Result

Show each of your fingerprints, with labelled arches, loops, whorls and composites.

Discussion

1. Looking at the examples above, classify each of your prints.
2. Find out the most common type of fingerprint pattern in your class.
3. Which of your fingerprints are the most similar?
4. Is there anyone in the class with a similar fingerprint to you?
5. Identify two scenarios where the uniqueness of fingerprints can be used, other than in solving crimes.

Conclusion

Summarise your findings about fingerprints and how these are used in forensics.

DISCUSSION

Do you think all individuals should have their fingerprints kept on file? Outline the pros and cons of this and share your findings with others in the class. Does the opinion of others change your thoughts at all?

on Resources

Video eLesson Creating a rolling fingerprint (eles-4219)

ACTIVITY: Analysing your handwriting

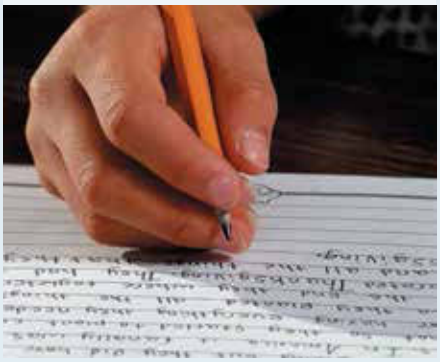

FIGURE 11.17 Handwriting can be used as evidence in many cases.

A magnifying glass bends light rays (refraction) to make things look bigger. If you use a magnifying glass to look closely at a sample of handwriting, you will see more clearly the slant of the writing, the curls of the letters, the pressure on the paper, and the height and width of the writing. All these are characteristic of your handwriting. Look at your own signature under a magnifying glass.

Comment on:

1. The style of your writing — the spacing, slant, size and curls of the letters.
2. The pressure of your writing on the page.
3. The consistency in your writing — do the same letters look identical each time you write them?
4. Any other observations.

Compare your writing to others. What do you notice?

CASE STUDY: Ransom notes

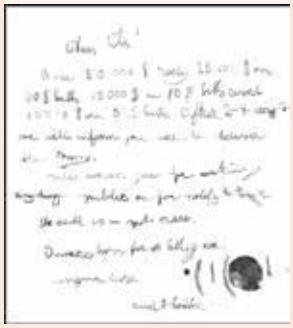

FIGURE 11.18 One of the ransom notes left by the kidnapper

In 1932, the son of legendary aviator Charles Lindbergh was kidnapped from his crib. Thirteen ransom notes were sent to the family and eventually $50 000 was handed to a man known as 'John' in return for a receipt and the details of where the child could be found. But the child was discovered dead.

A massive nationwide investigation was held, and one of the methods of investigation was a thorough analysis of the ransom notes. Almost all experts who examined the notes believed they were written by the same person. They thought that the writer was of German nationality and had spent some time in America. Eventually illegal German immigrant Bruno Richard Hauptmann was charged with the kidnapping.

ACTIVITY: Identifying handwriting

Collect two pieces of paper and write the word 'forensics' on both pieces of paper. You should use the same handwriting for both. Your teacher should shuffle all the papers and hand two out at random to each person.

By analysing the handwriting, move around the room to try and find the matching pieces of paper for each of your samples written by the same person.

11.4.3 The modern forensic toolbox

The modern forensic toolbox is more sophisticated and complex than the one used 100 years ago. Crime laboratories were set up around the world in the 1920s, and this meant a more controlled environment was required when collecting evidence.

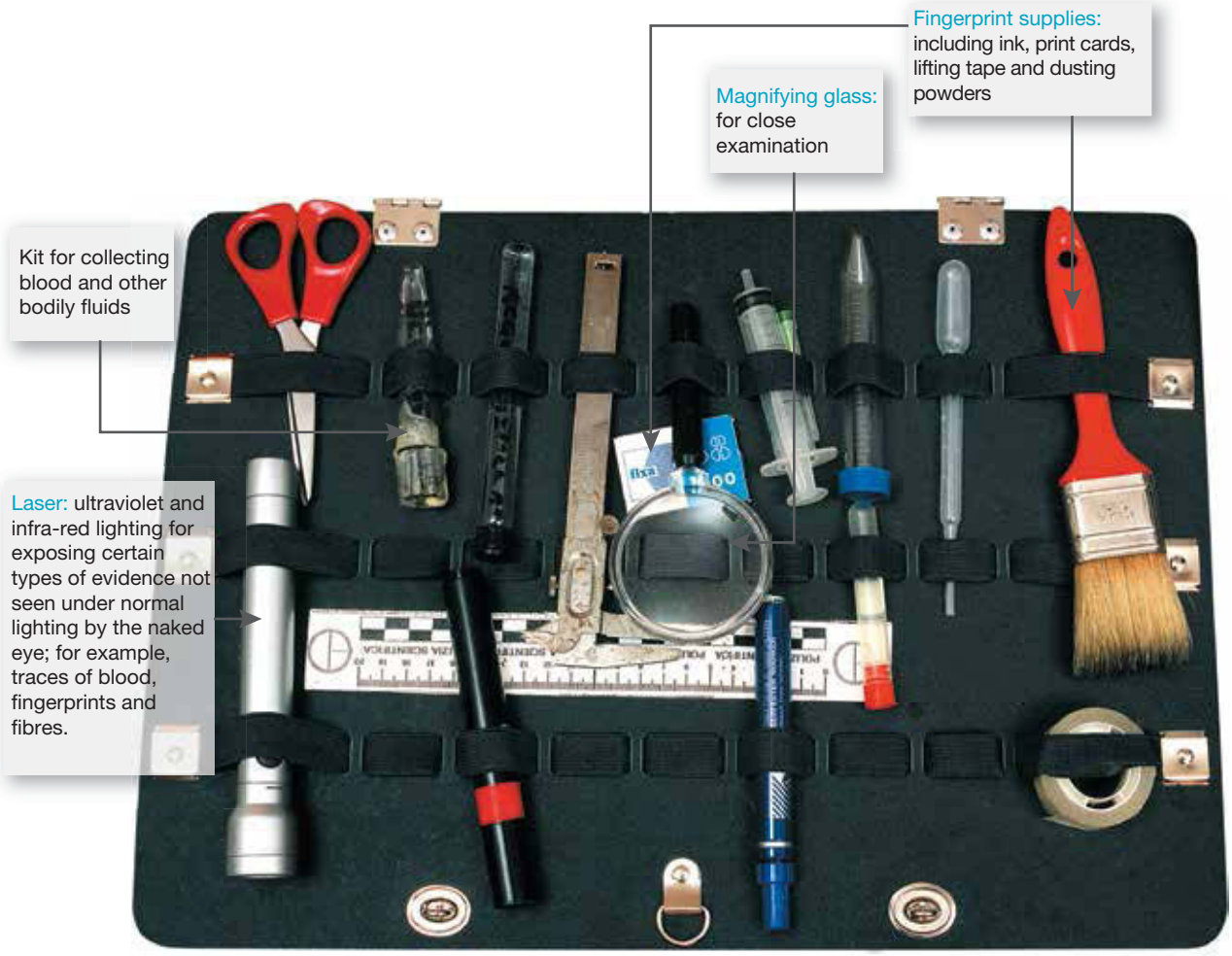

FIGURE 11.19 Some of the tools used in more modern forensic kits — what else might be used?

Forensic kits, as shown in figure 11.19, also contain:

- a camera — to record the scene, with a photograph documentation kit marking evidence
- a torch
- a sexual assault kit — for collecting evidence in rape or assault cases, one each for the victim and the suspect, including medical history forms, clothing collection bags, containers for debris such as nail scrapings, slides and boxes for swab collection, paper disk for saliva sample, and blood vials
- tape — to seal off the crime scene area (blue and white police tape)

- disposable protective clothing, masks and gloves
- a notepad and pens — to record observations
- an entomology kit — for collecting and preserving insect evidence, including gloves, jars, ethyl alcohol, labels, a scalpel, a spatula and tweezers
- paper, plastic bags and glass tubes — for collecting evidence
- a cast kit — with putty and frames for making casts of tyres, footwear, and tool mark impressions
- tweezers and cotton swabs — for collecting evidence such as hair and **fibres**
- labels for evidence
- a hazmat spill kit — for handling hazardous materials.

11.4.

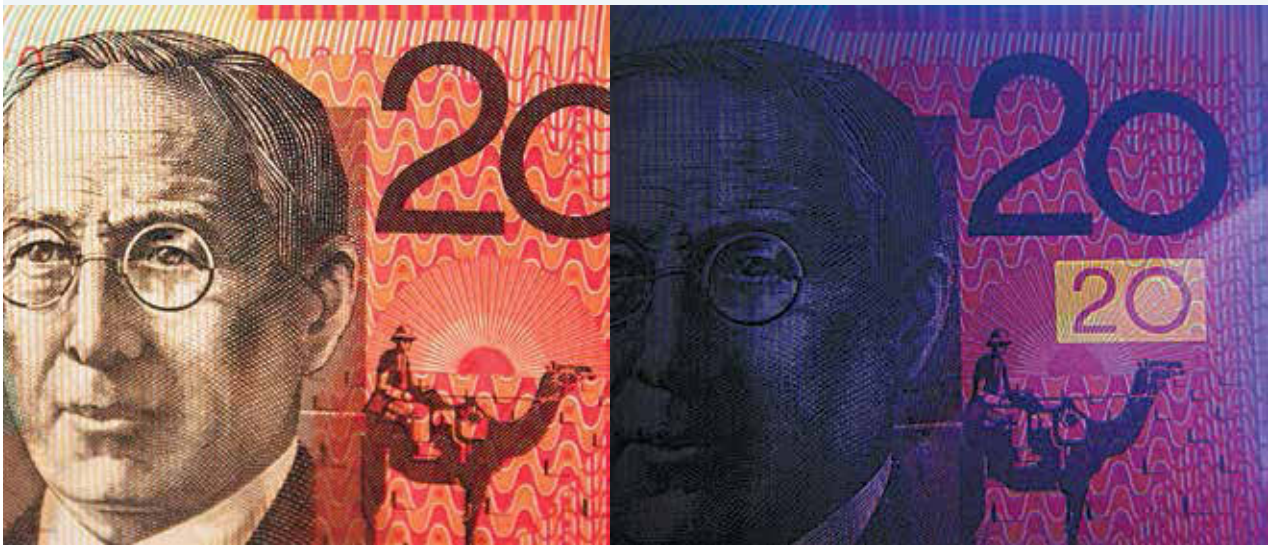

FIGURE 11.20 UV light can be used to explore counterfeit money.

4 Ultraviolet light

Ultraviolet light (UV light) is the band of wavelengths between visible light and x-rays on the electromagnetic spectrum. When exposed to this light source, many materials glow. Ultraviolet lights are used to identify many different types of evidence that cannot be seen in daylight, including fingerprints, **counterfeit** documents and **accelerants** in suspected **arson** cases. It can also be used to determine the fluorescent imprint that a **speedometer** needle leaves when determining how fast a car was going at the time of collision. The oil stains left on a road may assist in discovering the type of car driven as various oils glow differently under UV light.

fibres a thread that makes up a material such as a piece of clothing

ultraviolet light light that is invisible to the human eye but can be used to make certain substances glow

counterfeit an imitation or fake replica of money or a document

accelerants a substance that spreads fire easily

arson the criminal act of deliberately setting fire to property

speedometer the instrument that displays the speed of a vehicle such as a car or truck

elog-0727

INVESTIGATION F.3

Exploring UV light

Aim

To explore what type of objects are fluorescent under UV light

Materials

- UV lights
- various objects including money (coins and paper), glassware, substances/chemicals (such as lemon juice and detergent) and any other objects

Method

1. Place samples of different substances, such as lemon juice and detergent, on a piece of paper (only small amounts are needed).
2. Use a UV light to investigate different objects and note down your observations.
3. Touch different objects explored and examine this under UV light. Can you see any evidence that you touched the object?

Results

Copy and complete a table similar to what is shown. Remember to add a title to your table.

Object	Observation

Discussion

1. What types of objects are fluorescent under UV light?
2. Why are UV lights used in solving crimes?

Conclusion

Summarise your findings about the use of UV lights in forensic investigations.

11.4.

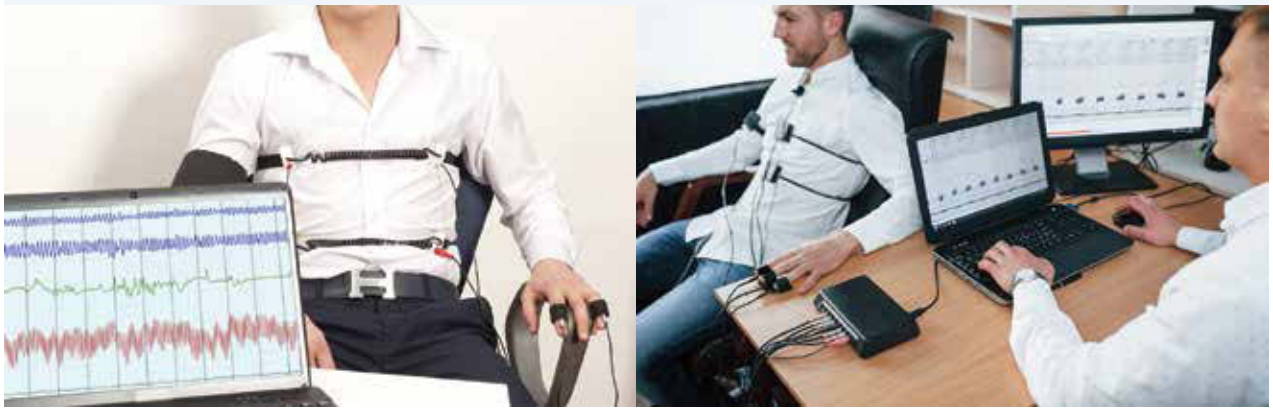

FIGURE 11.21 Polygraph tests can explore a response to a question, which can signify that an individual may be lying.

5 The polygraph

The polygraph, or 'lie detector', was invented in 1921 by medical student John Larson. Police began using the test in 1924 as a measure of testing if someone was lying. It works by placing a series of sensors on parts of the body that have involuntary stress reactions when an individual lies. When a person is asked questions, pens record measurements of pulses, perspiration, breathing and blood pressure on graph paper with each answer. Today, the sensors are much more accurate and the signals received are monitored electronically. But the polygraph still can't indicate that a suspect is lying, only that they have had a response to the question. However, modern polygraphs are very hard to fool!

ACTIVITY: Two truths and a lie

In small groups, play two truths and a lie (tell your teammates two true facts about yourself and one lie). See if others in your group can guess the lie. Have them write down a list of signs that made them think you were lying.

Repeat the activity, and see if you can adjust your behaviour to make your lie less obvious. Repeat this with all members of your group.

on Resources

eWorkbook Forensic toolkits (ewbk-6502)

assesson Additional automatically marked question sets

11.4 Exercise

learnON

To answer questions online and to receive **immediate feedback** and **sample responses** for every question, go to your learnON title at www.jacplus.com.au.

Select your pathway

LEVEL 1	LEVEL 2	LEVEL 3
Questions	Questions	Question
1, 4, 7	2, 5, 9, 10	3, 6, 8, 11

Remember and understand

1. List three items a crime scene investigator might have carried one hundred years ago.
2. What is the Bertillon method?
3. Explain how the polygraph works.
4. List three items a modern crime scene investigator carries in their toolbox that an investigator didn't have one hundred years ago.
5. How is an arch fingerprint different from a loop?

Apply and analyse

6. Describe how ultraviolet light can be used to identify evidence. Provide three clear examples.
7. Investigators who relied on a magnifying glass one hundred years ago would have found it very useful. What evidence, besides handwriting, might they have examined with it?
8. Explain why you think fingerprint evidence would be more accurate than the Bertillon method.
9. a. Looking at the contents of the two forensic toolboxes, what methods are still in practice today and how have they changed?
   b. Predict some changes these methods may have in the future.

Evaluate and create

10.

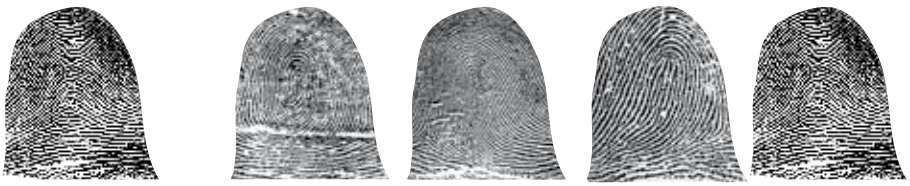

SIS Police fingerprinted four suspects. By comparing the fingerprints with the fingerprints found at the crime scene, decide which suspect was at the scene. Justify your response, referring to the different components of the fingerprints.

Fingerprint from scene | Suspect 1 | Suspect 2 | Suspect 3 | Suspect 4

11. Using online resources, investigate and report on:
    a. the pros and cons of the polygraph. Is it considered a reliable modern tool? Why?
    b. the Charles Lindbergh abduction case. What other piece of evidence left at the scene was a major factor in convicting Hauptmann? Explain the investigation.
    c. the tools that are contained in a Hazmat spill kit.

Fully worked solutions and sample responses are available on your digital formats.

11.5 Discovering the truth through forensics

LEARNING INTENTION

At the end of this subtopic you will be able to explain how DNA can be used in forensic investigations to solve crimes.

11.5.1 An old crime solved

The developments in forensic technology over the past one hundred years have helped some old mysteries be revisited, and solved.

In 1874, six prospectors became trapped in heavy snow at Lake City, Colorado. Only one prospector, Alferd Packer, made it back to civilisation. He told varying tales of how the others had died, and said that some had eaten the dead to stay alive. Packer looked fit and healthy and authorities were suspicious. Eventually he was convicted of five counts of manslaughter and sentenced to 40 years in prison. Since his conviction, there have been many rumours in the Wild West about what had really happened. Some believed Packer was innocent, while others believed he was guilty and that he had eaten his victims.

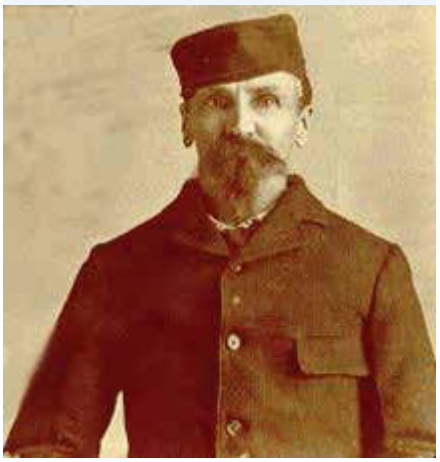

FIGURE 11.22 Alferd Packer, known as The Colorado Cannibal

In 1989, a forensic investigator exhumed the victims' bodies, hoping to determine what had happened. Packer had sometimes said that the men died of starvation or accidents, except for one who was shot. Using modern anthropological techniques, the investigator found that the bones showed the men had died violently, trying to defend themselves, and they had been de-fleshed by knives. Four of the skulls had been struck with a blunt object. The investigator's conclusion was that Packer's plea of innocence was entirely false.

11.5.2 Human codes

The cells that make up living things contain information. For the living thing it belongs to, this information is like a recipe. Information is stored in DNA (deoxyribonucleic acid), which is the individual genetic code of each person that determines their physical makeup. DNA is different for different people, but the DNA in all of the cells of any one person is the same. Only identical twins have the same DNA as each other.

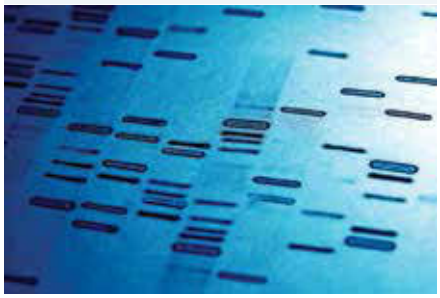

FIGURE 11.23 A DNA profile is a representation of an individual's DNA, providing a 'genetic fingerprint'.

A single drop of blood found at a crime scene contains information about the person it came from. DNA profiling is a test that compares blood from a crime scene with that of a suspect. Actually, it's not just blood that can be used in this test. Body fluids, like saliva, hair roots and dead skin cells, can be tested as well. Humans drop hair and skin cells all the time and criminals often leave DNA evidence behind. Scientists can even trace the path of a piece of paper from the DNA left by people who have touched it.

DNA is usually used to help solve a crime in two ways. If a suspect has not been identified, biological evidence can be taken from a crime scene and analysed, then compared to the profiles of known offenders who are already in criminal DNA databases. If a suspect has been found, then their DNA can be directly compared to that found at the crime scene. DNA not only identifies criminals, but has been used in recent years to prove

the innocence of some prisoners. There have been many cases over the past two decades where old DNA evidence, seized from a crime scene decades ago, has not matched the profile of the person in jail.

Kirk Bloodsworth was the first man in the US to be exonerated for a crime for which he was sentenced to death. In 1985, he was convicted of the sexual assault and murder of nine-year-old Dawn Hamilton. He protested his innocence, but at the time DNA testing was not used. In 1992, after DNA testing had become more common, prosecutors agreed to let the Forensic Science Associates examine a small stain found on the victim's clothing. They concluded it did not match Kirk's genetic profile, and in 1993 he was released from prison. One year later, the stain was checked against the DNA profiles of convicted sex offenders, and a man named Kimberly Ruffner was identified — a man Kirk had lifted weights with in the prison gym.

DISCUSSION

In groups of three or four, create a list of arguments for and against all people providing a DNA sample to keep on police records. Share your list with the rest of the class during a class discussion.

CASE STUDY: DNA profiling

Samples of blood, body fluids or skin that are collected from the crime scene are taken to a laboratory.

DNA is removed from the sample. Separating enzymes cut the DNA into small pieces at specific points.

The pieces of DNA from different samples are lined up across a jelly-like substance.

When electricity is passed through the sample, the pieces of DNA spread across the jelly-like substance. As the pieces spread, they form a pattern on the autograph.

DNA samples collected from a suspect go through the same process as the sample from the crime scene.

The autograph is for matching pieces of DNA from the different samples.

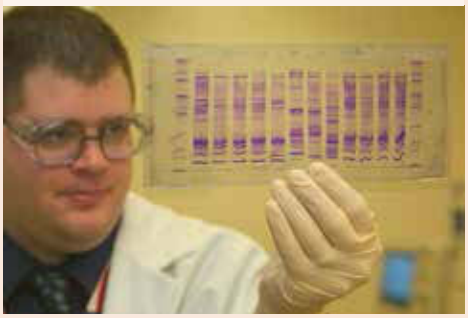

FIGURE 11.24 The pattern that DNA from the crime scene forms on a profile is compared to the patterns of DNA from the suspects.

11.5.3 The power of a testimony

Forensic scientists are regularly called to give evidence in court on what they think happened. Sometimes, interpretations of forensic evidence are incorrect. Below is an example of how the opinions of forensic scientists first sent a woman to jail, and then later released her.

One of the most famous criminal cases in Australian history began with Lindy Chamberlain's claim, in 1980, that a 'dingo stole my baby'. Blood was found in the tent the child had been sleeping in, near Uluru, but no photos were taken. Police were suspicious of Lindy's claim, and in 1982 she was found guilty of murdering her baby. As there was no body found, no weapon, and no motive established, the case against her was built largely on the evidence of two forensic scientists.

- A forensic biologist stated she had found evidence of blood throughout Lindy's car. She took scrapings from the car, placed them on filtered paper and added a solution called orthotolidine, which is used to identify the presence of blood. They showed up bright blue and the biologist said this proved there was once blood all through the front of the vehicle, as well as on the zipper of a camera bag kept in the car.

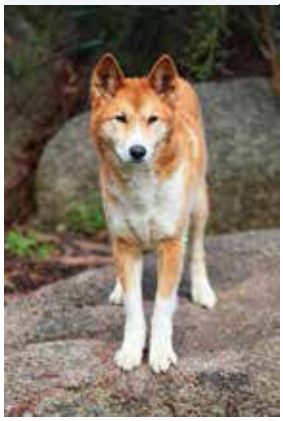

FIGURE 11.25 A dingo was responsible for the death of Lindy Chamberlain's baby.

- A forensic odontologist told the court that the damage to the jumpsuit found at the scene showed no evidence of either tooth marks or saliva from a dingo. He concluded that the jumpsuit had been cut with scissors.
- Lindy was found guilty and sentenced to life imprisonment. In 1986, the case was re-opened and two years of investigations followed. This time, different scientists came up with very different conclusions.
- Lindy's car was investigated again, this time by the Victorian Forensic Laboratory, who stated no traces of blood could be found. It was revealed that what the first forensic biologist thought was blood was in fact sound deadener, a substance used by car manufacturers. The experiments found that orthotolidine, used by the first investigator, also picks up traces of copper oxide which is found in sound deadener.
- With the assistance of a microbiologist and a chemist, an investigator carried out months of experiments, finding that half the time dingoes tore fabric, and at other times they cut it, with their teeth.

Lindy was released from jail in 1986, and awarded $1.3 million in compensation. A movie was made in 1998 to tell the story. It was called *Evil Angels* and starred Meryl Streep as Lindy and Sam Neill as her husband Michael.

on Resources

eWorkbook Using DNA evidence to solve crimes (ewbk-6504)

Weblink The story of Lindy Chamberlain — 40 years on

Video eLesson Comparing and matching DNA profiles (eles-4220)

assesson Additional automatically marked question sets

11.5 Exercise

learnon

To answer questions online and to receive **immediate feedback** and **sample responses** for every question, go to your learnON title at www.jacplus.com.au.

Select your pathway

LEVEL 1	LEVEL 2	LEVEL 3
Questions	Questions	Questions
1, 3	2, 4, 6	5, 7, 8

Remember and understand

1. What type of forensic scientist looked at the bones of Alferd Packer's victims?
2. What is DNA?
3. Who would have the same DNA?
4. How is DNA used in forensic science?
5. What experiments did the first biologist and odontologist carry out in the Lindy Chamberlain case?

Apply and analyse

6. Kimberly Ruffner was a convicted offender whose DNA profile was already on file. What could police have done to exonerate Kirk Bloodsworth sooner?
7. What do you think the second set of forensic investigators did differently in the Lindy Chamberlain case?

Evaluate and create

8. SIS Research a miscarriage of justice that has been overturned by DNA evidence. present your findings to the class as a speech.

Fully worked solutions and sample responses are available on your digital formats.

11.6 Clues from blood

LEARNING INTENTION

At the end of this subtopic you will able to analyse blood patterns and will understand how the determination of blood type can help in forensic investigations.

11.6.1 Splat!

Even a tiny amount of blood left at a crime scene can give scientists and detectives valuable information. Bloodstains can tell investigators who was at the crime scene and what might have happened. Saliva and dead skin cells can also be traced back to an innocent bystander or a suspect.

FIGURE 11.26 Blood falling straight down from a low height leaves an almost perfect circular drop. When blood drops from a greater height, there is a ring of small drops around the central drop.

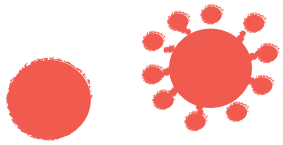

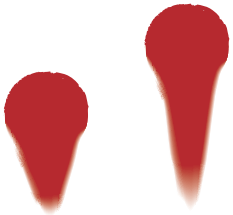

FIGURE 11.27 Blood that drops from an angle leaves a trail. The trail shows the direction in which the blood travelled.

Movies often show criminals cleaning up after a crime. They wash their clothes and wipe up blood spills. But forensic scientists can still detect traces of blood, even if it has been washed away. If crime-scene investigators believe that there may have been blood around, the area is treated with a fluorescent chemical such as luminol, which makes the blood fluorescent and visible under ultraviolet light. The treated blood is easy to see under ultraviolet light, as shown in figure 11.28.

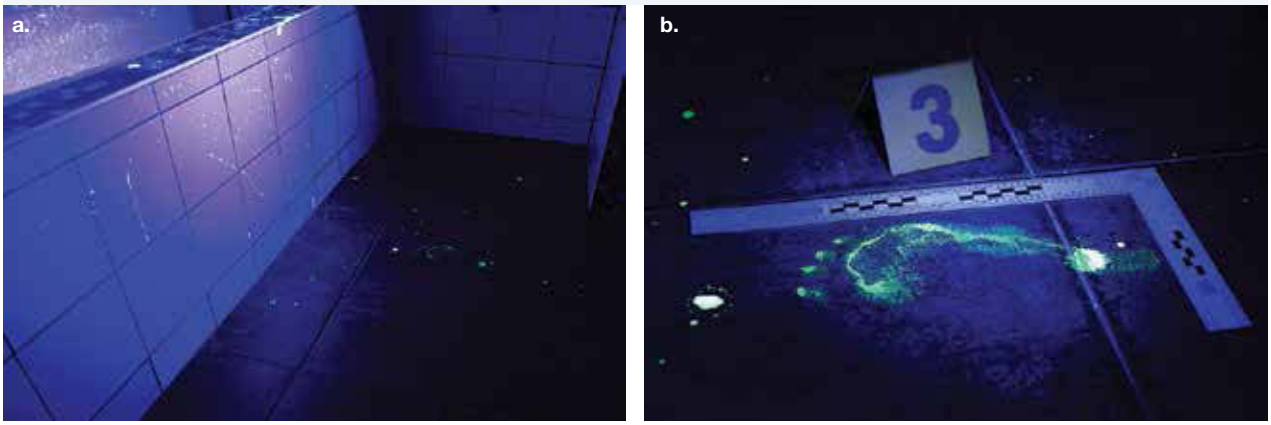

FIGURE 11.28 UV light allows blood to be seen — **a.** stains of blood in a bathroom and **b.** a bloody footprint under UV light.

An arc of blood spatters forms when the victim pulls away from an impact. The number of arcs tells how many impacts there were on the victim. Forensic scientists can even tell if the **assailant** was left- or right-handed. The pattern of blood splatters provides lots of information about what occurred during a possible crime.

assailant someone who physically attacks another person

elog-0729

INVESTIGATION F.4

Exploring blood splatters

Aim

To observe how blood splatters appear in different conditions

Materials

- fake blood
- pipettes
- butchers paper (at least 6 sheets)
- ruler
- protractor
- gloves
- plastic knife
- clipboard
- white paper

Method

Before you begin, write a clear hypothesis for each part of this investigation.

Part A: Effect of height on blood splatters

1. Fill the pipette with fake blood.
2. Release a drop of fake blood onto the butcher's paper, from 10 centimetres above the surface, and label this.
3. Repeat this by releasing a single drop of blood from 20 centimetres.
4. Continue repeating step 2, increasing the height by 10 centimetres each time, up to 1 metre.
5. Label all your results, and sketch your findings in the results, as well as including a measurement for each.

Part B: Effect of angle of impact on blood splatters

6. Place a piece of white paper on a clipboard. Release a drop of blood from 30 cm above.
7. Angle the clipboard to 10° and release a drop of blood, labelling this drop as 10°.
8. Repeat this process, adjusting the angle of the clipboard each time by 10°, up to 60°.
9. Sketch and record your findings, measuring the size of each blood splatter.

Part C: Effect of speed on blood splatters

10. Dip a plastic knife in the fake blood.
11. Holding the knife in your hand, walk slowly along a long piece of butcher's paper, allowing the blood to drip, and sketch the pattern in your results.)
12. Dip another plastic knife in fake blood. Repeat the previous step (ensuring you are holding the knife at the same height), but walk at a medium pace.
13. Dip another plastic knife in the fake blood and walk quickly along the butcher's paper.

Results

1. Sketch your results for each investigation and outline your observations.
2. Record the size of each blood drop in an appropriate table.

Discussion

1. In each of the parts, identify the independent and dependent variable.
2. In each of the parts, identify the controlled variable.
3. Describe how a blood splatter is impacted by:
   a. the height of the drop
   b. the angle of the drop
   c. the speed of a walking individual.
4. What differences would you expect in the three above parts if a greater amount of blood was used?
5. Design an investigation that explores differences in blood splatters between right and left-handed individuals.
6. Sometimes, rather than blood splatters, handprints or footprints are instead found. Outline some factors that you think would affect handprints and footprints.
7. An individual has blood covering their hands and claps their hands to remove some of the blood. Sketch what you would expect to see in a blood splatter in this scenario.

Conclusion

Summarise your findings about the effect of height, angle of impact and speed on blood spatters.

11.6.2 Types of blood

All human blood looks the same, but there are actually several different types of blood. In a laboratory, blood is tested to find out which of the four main groups — A, B, AB and O — it belongs to. Each of these groups can be further sorted into positive or negative. For example, a person could be A+ or A–, B+ or B– and so on.

Finding a blood type at a crime scene that matches the blood type of a suspect does not mean that the suspect was there. Many people share the same blood types. But comparing blood types does narrow the search. Blood can also be analysed for diseases or other features that link the sample more closely to a suspect.

If the blood types of samples from the crime scene don't match the suspect's blood type, then the suspect can be cleared.

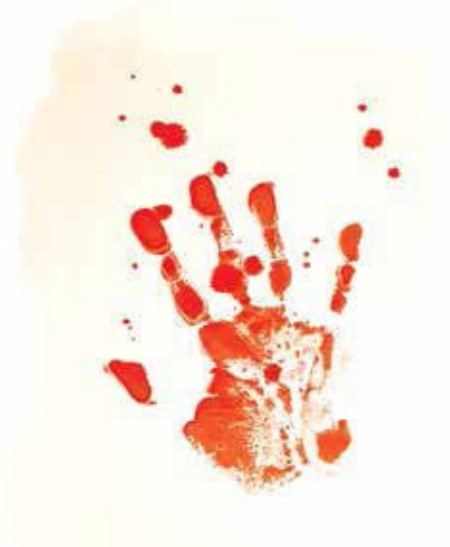

FIGURE 11.29 You cannot tell the type of blood by looking directly at it.

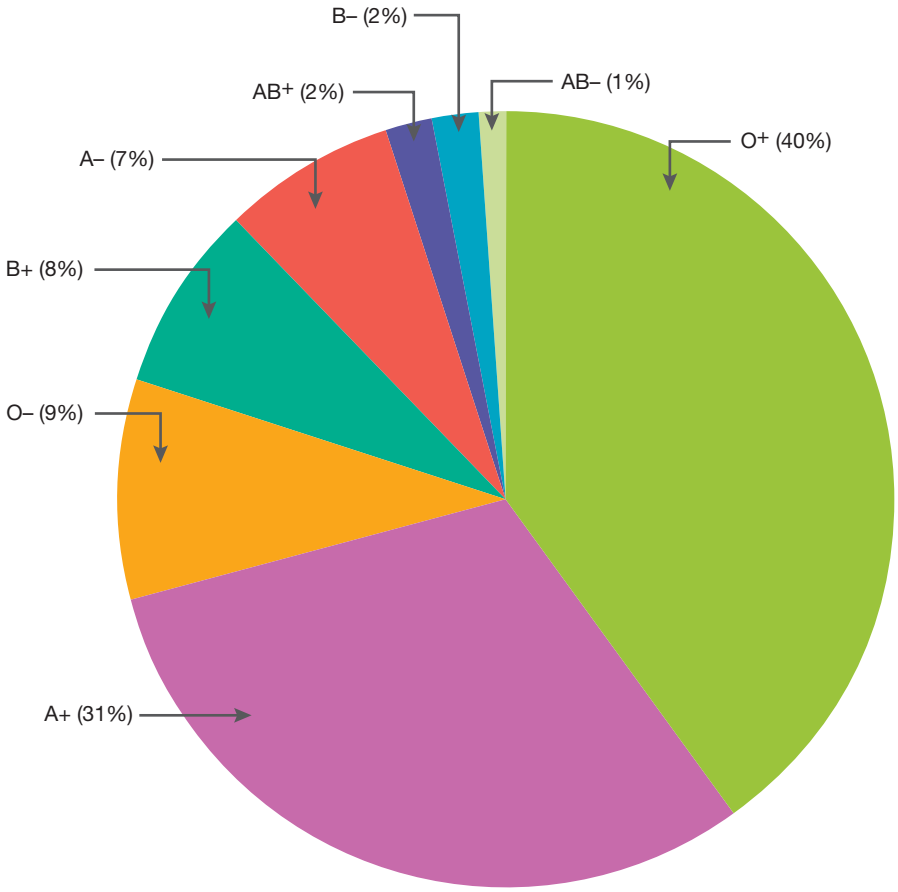

FIGURE 11.30 Percentage of Australians with each blood type

DISCUSSION

Even though many people can have the same blood type, blood type analysis can still be useful in solving crimes. Discuss with those around you if you agree with this statement, and as a group come up with your answers and share with the others in the class.

on Resources

eWorkbook	Evidence from blood (ewbk-6506)
Weblink	Australian Police — Bloodstain pattern analysis
assesson	Additional automatically marked question sets

11.6 Exercise

learnon

To answer questions online and to receive **immediate feedback** and **sample responses** for every question, go to your learnON title at www.jacplus.com.au.

Select your pathway

LEVEL 1	LEVEL 2	LEVEL 3
Questions	Questions	Questions
1, 2	3, 5, 7	4, 6, 8

Remember and understand

1. List the eight different blood types.
2. a. What is the most common blood type in the Australian population?
   b. What is the least common blood type in the Australian population?

Apply and analyse

3. Explain how blood at the scene could be used to show that a suspect was not at a crime scene.
4. A suspect has the same blood type as a sample found at a crime scene. Why is this not enough evidence to prove that the suspect was actually at the scene?
5. The chemical used to make bloodstains visible is called luminol. Suggest a reason for this name.
6. Use the internet to research how DNA profiles are produced. Find out the probability of two different DNA profiles matching.

Evaluate and create

7. SIS Research blood types globally.
   a. Create a pie graph, similar to the one shown in figure 11.30 showing the percentage of people with each blood type globally.
   b. How do these figures differ from the figures in Australia?
8.

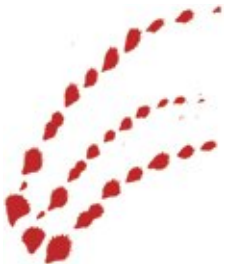

SIS The provided diagram shows the blood spatter pattern at a crime scene.
   a. Which direction was the blood travelling in when it hit the ground?
   b. How many blows did the victim receive? Explain your answer.
   c. Design an investigation that would allow you to observe the effect of direction and number of blows (or wounds) on a blood splatter.

Fully worked solutions and sample responses are available on your digital formats.

11.7 Clues in hair, fibres and tracks

LEARNING INTENTION

At the end of this subtopic you will be able to explain how evidence can be obtained from hair, fibres and tracks in forensic investigations.

11.7.1 Evidence

Wherever we go we leave some evidence behind and take some with us. Strands of hair or fibres from clothes, furniture and carpets can provide strong evidence that a suspect has been at a crime scene. Even the most careful criminals can't stop microscopic fibres sticking to their shoes. They may not realise that they have left a single strand of hair behind at a crime scene. Many hairs and fibres look the same, until they are examined under a microscope.

FIGURE 11.31 Even the tiniest hair or fibre can be found at a crime scene to assist in solving forensic cases.

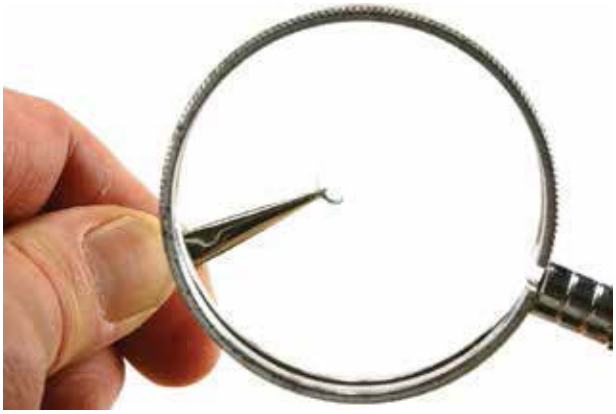

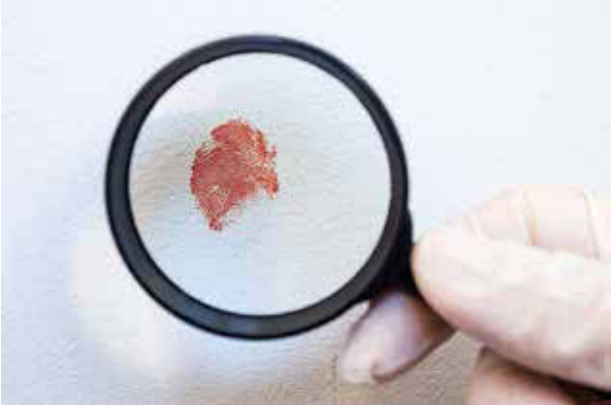

11.7.2 Clues found in fabric

A forensic scientist compares fibres found at a crime scene, or on a victim, with those found on suspects' clothes, in their homes or in their cars. Under the microscope, a forensic scientist can also tell if fibres at the crime scene had been cut or torn. This helps them to piece together what may have happened during the crime. Fabrics are made from either natural or man-made fibres woven together. Some fabrics are a combination of different fibres. Under a microscope, each type of fibre looks different.

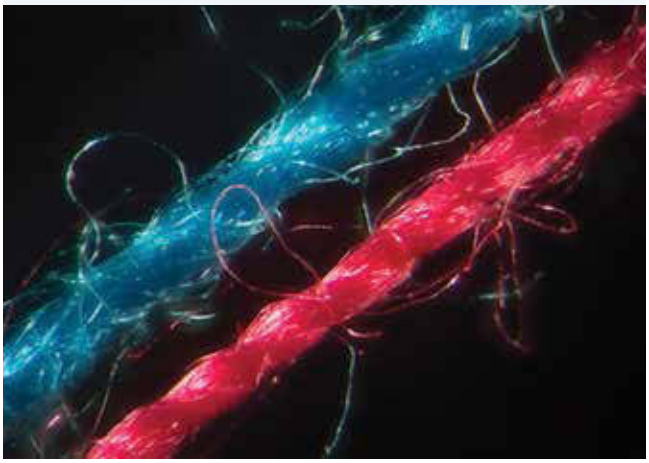

FIGURE 11.32 Acrylic fibres seen under a microscope

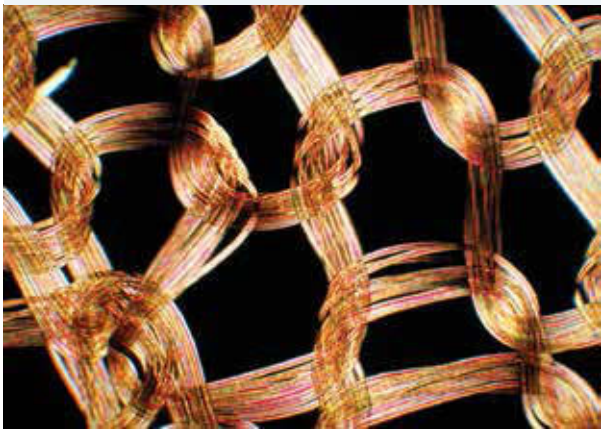

FIGURE 12.33 Nylon fibres seen under a microscope

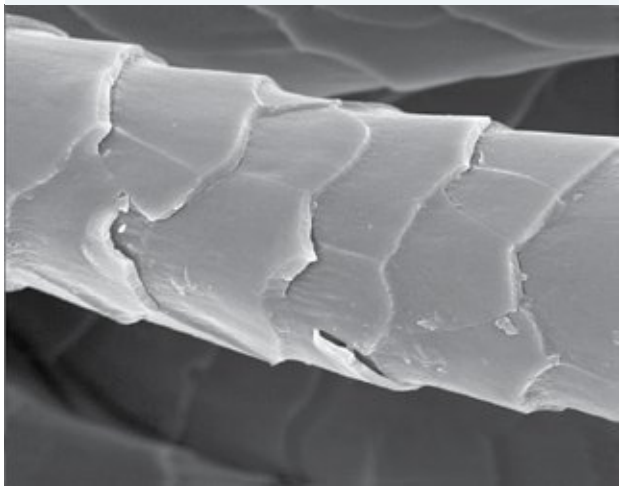

FIGURE 11.34 Merino wool fibres seen under a microscope

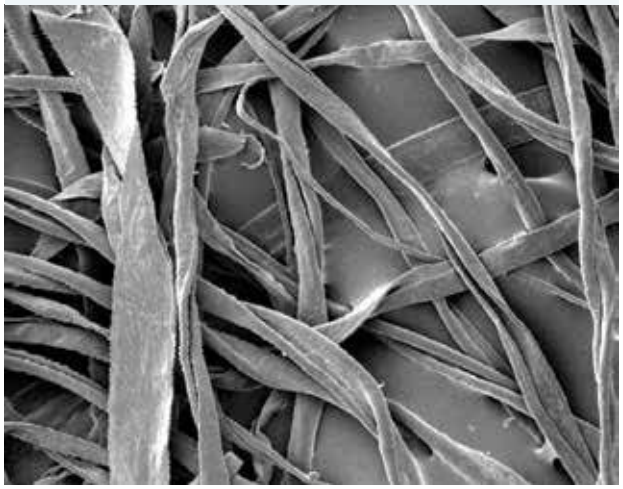

FIGURE 11.35 Cotton fibres seen under a microscope

11.7.3 Hair

By looking at hair samples under a microscope, forensic scientists can tell whether the sample belongs to a human or a different animal. The scaly, outer covering called a **cuticle** is different in each animal species.

With a microscope, the thickness, **coarseness**, colour and structure of hair can be checked. Scientists can even tell what type of shampoo has been used to wash the hair. A strand of hair found at a crime scene can be checked with a **comparison microscope** against hair from a suspect. A match between the hairs could be used as evidence to show that the suspect was at the scene.

Hair that has been pulled out can have skin or other substances stuck to it. DNA testing can link these hairs directly to a suspect.

cuticle the outer layer of hair
coarseness roughness
comparison microscope a microscope that allows two samples to be viewed simultaneously

FIGURE 11.36 Forensic scientists can tell if a hair sample has come from a person with curly, wavy or straight hair. Scientists can even sometimes tell the ethnic background of the person from their hair.

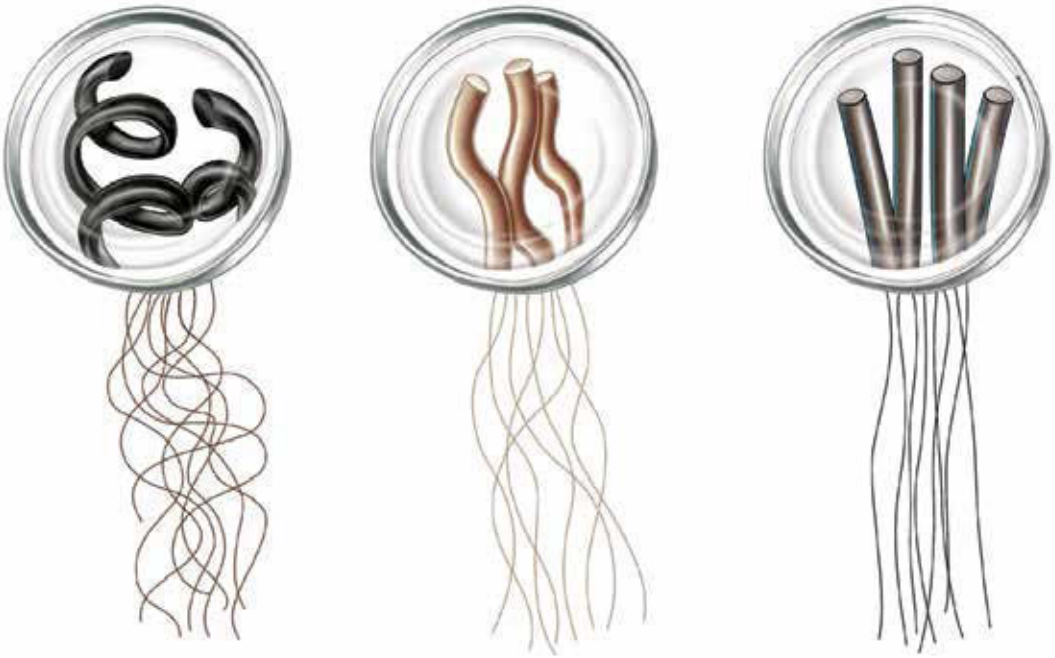

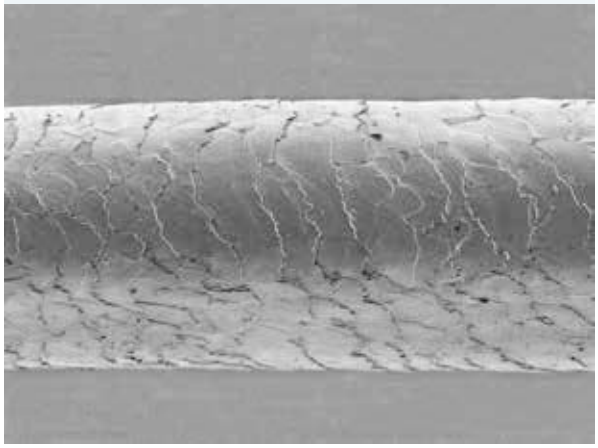

FIGURE 11.37 Human hair

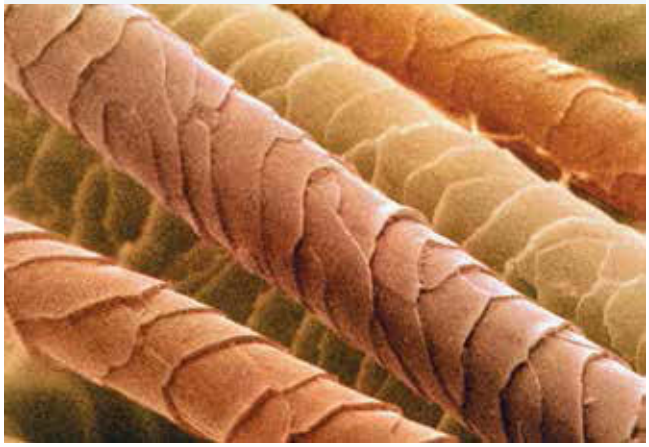

FIGURE 11.38 Dog hair

elog-0731

INVESTIGATION F.5

Comparing animal and human hair

Aim

To compare hair samples

Materials

- microscope, lamp and slides
- tweezers
- tape
- animal hair
- feather
- human hair
- samples of fibres

Method

1. Write a clear hypothesis for your investigation. What do you expect to see in each sample?
2. Set up the microscope.
3. Tape a sample of animal hair, human hair and a feather to the microscope slides. You may need tweezers to help position the hairs on the slides.
4. Repeat this with any other samples you may have.
5. View the slides under the microscope.

Results

Sketch your observations of each hair or fibre under the microscope, ensuring you include the magnification (10 x the magnification of the objective lens).

Discussion

1. What are the main features of your samples?
2. Explain some of the main differences you observe.
3. Explain any similarities you observe.
4. Compare your results with your peers. Did you have similar results? Justify why/why not.

Conclusion

Summarising the findings of your investigation, describe the differences between different hairs and fibres under the microscope.

11.7.4 Tracks as evidence

Footprints and shoe prints

Footprints and shoe prints can be used as evidence in crimes, providing information about the feet of an individual and about the shoes being worn.

More often than not, individuals are wearing shoes during a crime. Marks on the ground can help narrow down suspects in a crime — whether they be 2D markings, such as markings made by a dirty or bloody shoe, or 3D impressions, such as shoe prints across a muddy path. Some different examples of these are shown in figures 11.39 and 11.40.

Shoe print analysis can help determine the size of the shoe. This, in turn, can allow for an estimate on height. In 3D impressions, shoe prints can also provide information that can help estimate the weight of an individual. Similar to fingerprints, they can be classified as latent, patent (visible) or plastic impressions.

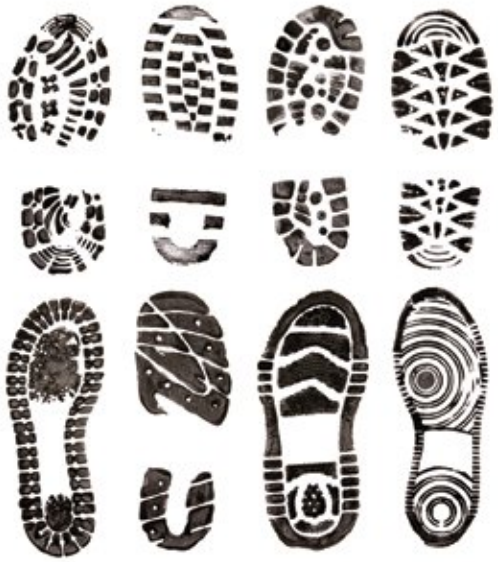

FIGURE 11.39 Shoe prints can have lots of variety.

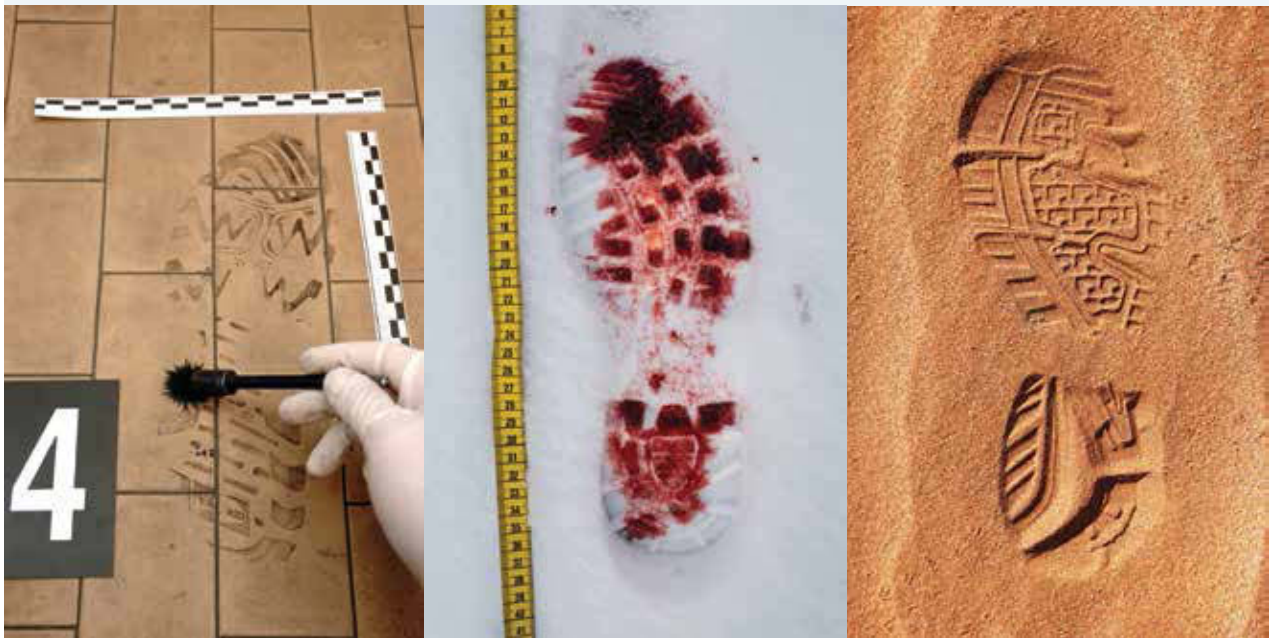

FIGURE 11.40 Shoe prints can be 2D or 3D impressions.

While many shoes may leave similar shoe prints, other information can also be seen. For example, a missing aspect of a shoe print might be due to a bit of missing rubber or a rock lodged in the sole, which can help determine a suspect was at the scene of a crime.

Investigators often take photographs of shoe prints or make casts, allowing for the shoe prints to be explored in detail.

elog-0733

INVESTIGATION F.6

Analysing shoe prints

Aim

To investigate shoe prints left by different members of the class and identify who they belong to

Materials

- butcher's paper or white paper
- anything that can allow a print to be made, such as dirt, washable ink or rolled-out (flat) playdough (ensure it can come off your shoes so you don't leave marks everywhere)
- detergent
- paper towel

Method

1. Lay a piece of paper flat on the ground
2. Cover the base of one shoe with a substance that can make an impression.
3. Allow the print to dry and write a number on it. (Your teacher should assign each student a number; do not share your number with others.)
4. Carefully wash any residue off your shoe using detergent and paper towel.
5. Look at each shoe print around the room and try to identify each shoe.

Results

Create a results table similar to what is shown below to record your findings. Remember to add a title to your table.

Shoe print number	Individual whose shoe print I think this belongs to	Individual whose shoe print this actually belongs to
1		
2		

Discussion

1. Explain how you identified each shoe print.
2. How accurate were your findings?
3. What improvements would you make to help improve your identification?
4. Do you think a shoe print alone can be used to convict an individual? Justify your response.

Conclusion

Summarise how shoe prints can be used to determine a person's identity.

Tyre tracks

Tyre tracks leaving or entering the scene of the crime can often be used in forensics to help determine those present.

Similar to footprints, tyre marks differ between tyres. Differences may be due to:

- the age of a tyre
- the type of tyre
- the brand of tyre
- the type of car
- the tyre alignment on the car
- markings on the tyre (for example, some tyres may have dents or sections that have chipped off).

As well as this, the tyre tracks across all four tyres in a car may be slightly different, providing a unique profile for a specific car.

Tyre marks can be 2D marks, such as skidmarks across a road during a hit and run, or 3D impressions, such as when a car travels through a muddy field or snow. Similar to fingerprints, they can be classified as latent, patent (visible) or plastic impressions.

These tracks may be examined through searchable databases from different type manufacturers, which may help narrow down the type of vehicle used. Tyre reference prints may also be taken from a suspect's car and compared to tyres left at a crime scene.

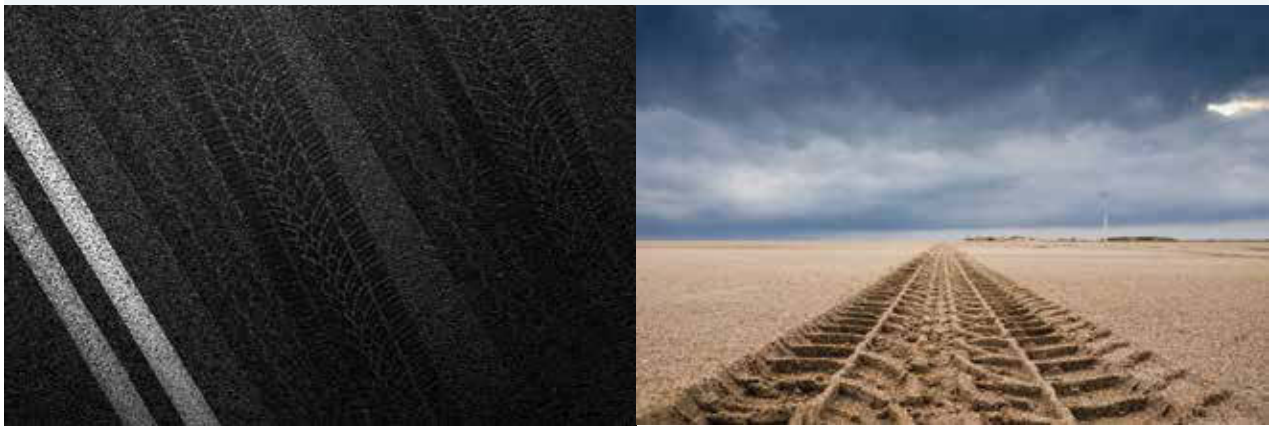

FIGURE 11.41 Different tyre tracks may assist in forensic investigations.

DISCUSSION

A crime was committed at your school, and a student was found to have stolen money from the school canteen. On the floor of the canteen was a piece of hair, a piece of fibre and a shoe print. You are only allowed to investigate two of these to determine the culprit. As a class, discuss which two you would select and why.

on Resources

Weblink	Different evidence used in forensics
eWorkbooks	Exploring fibres, hair and tracks (ewbk-6508)
	Read my lips (ewbk-6500)
assesson	Additional automatically marked question sets

11.7 Exercise

learnon

To answer questions online and to receive **immediate feedback** and **sample responses** for every question, go to your learnON title at www.jacplus.com.au.

Select your pathway

LEVEL 1	LEVEL 2	LEVEL 3
Questions	Questions	Questions
1, 2, 4	3, 5, 7	6, 8

Remember and understand

1. Why do hairs or fibres found at a crime scene need to be compared under a microscope?
2. MC Select the option that correctly completes the sentence. A cuticle is:
   - **A.** the same in each animal species
   - **B.** found only on humans
   - **C.** the scaly, outer covering of a hair
   - **D.** not useful in an investigation.

Apply and analyse

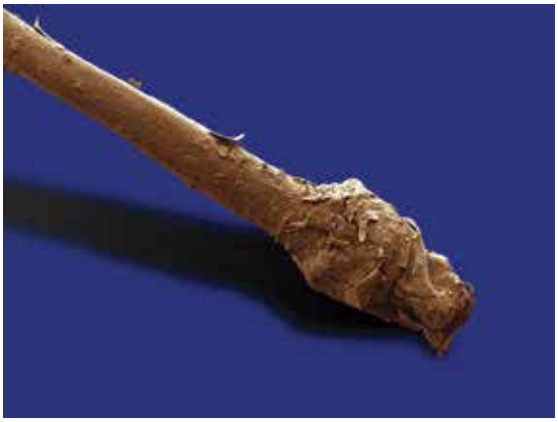

3. Identify the hair shown as either dog hair or human hair. Explain the reasons for your decision.
4. Describe what information footprints and shoe prints may provide at a crime scene.
5. An individual's car was found to match tracks that were seen leaving the crime scene.
   a. Would this be sufficient evidence for a conviction?
   b. What other evidence might police need to support a conviction?

Evaluate and create

6. SIS A detective found a small clump of human hairs at a crime scene. The hairs all showed evidence that they had been pulled out rather than falling out naturally.
   a. What might this suggest about what happened at the scene?
   b. What other tests could be applied to these hairs to help solve the crime?
   c. Write a brief report summarising the evidence and implications from this crime.
7.

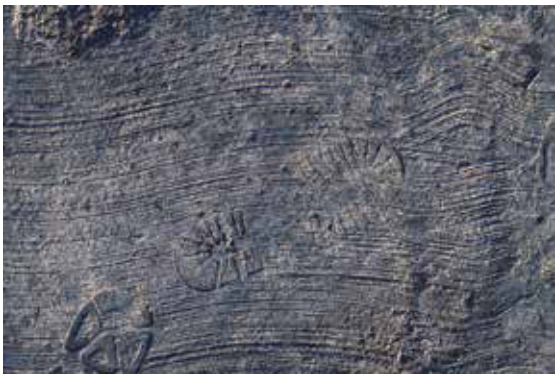

SIS The following shoe print was found in concrete outside a store where a robbery had occurred 30 minutes earlier.

   a. What conclusion may police draw from this?
   b. How many different shoe prints can be seen?
   c. The shoe prints belonged to a Mr P. Hollands. Write a script outlining the questions the police would ask Mr Hollands.
8. SIS Design an experiment to compare the properties of different fibres or fabrics. Properties that could be compared include:
   - strength
   - elasticity
   - absorption ability.

Fully worked solutions and sample responses are available on your digital formats.

11.8 Life as a forensic scientist

LEARNING INTENTION

At the end of this subtopic you will have a deeper understanding of the job involved for a forensic scientist and will be able to explain the misconceptions caused from crime TV shows.

SCIENCE AS A HUMAN ENDEAVOUR: An interview with forensic scientist Rob Hayes

Rob loves his job because . . .

There are three different areas I get a buzz out of. The first is discovering something that has real significance to a case; that could be finding some unique components of a paint layer and connecting it to a suspect. For instance, if somebody painted a car to disguise it, and painted it close to another car, then you might get overspray. Sometimes the colour pigments are rare, and restricted to a certain time period or model of a car. Repair paints are often very different to original finishes, and so they are easy to identify. Another major thing I like is the variety of work and being part of a team. I also love learning about the amazing forensic techniques and instruments that are being researched and developed — the futuristic stuff is so interesting!

FIGURE 11.42 Rob Hayes

Job title: Innovation coordinator for Forensics

Employer: Victoria Police Forensics Services Department

Qualifications: Bachelor of Science in Chemistry and Pharmacology

Responsibilities: Rob is a specialist in paint and its composition, and uses his knowledge of chemistry to analyse chemical trace evidence in police investigations. Rob's other responsibility is to coordinate research and innovation in new techniques and technologies across many disciplines, within the lab.

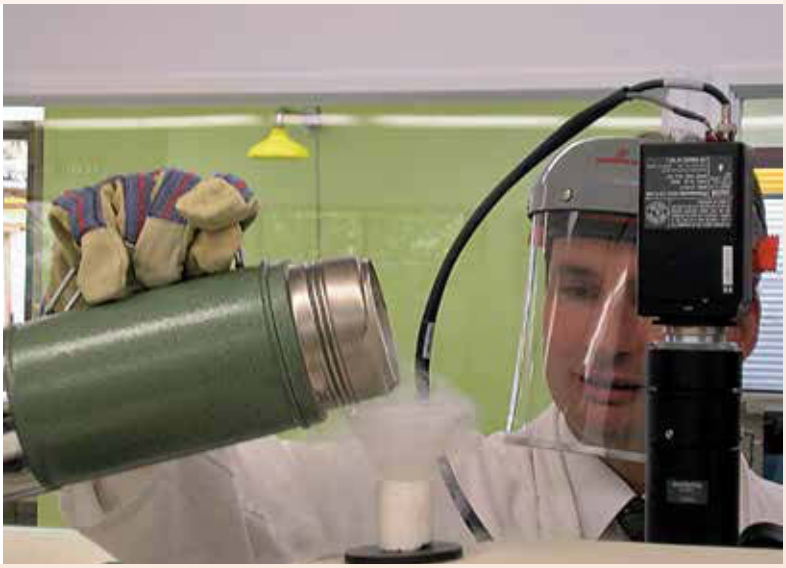

Another day at the office

Ah. A typical day, this varies a lot. A forensic scientist could be doing anything from an investigation in the lab; an example is washing a $5 note with solvents and analysing the material that comes off it for evidence of drugs. Or, they could spend the day writing up a statement or report.

He can be called on to assist with all types of crimes

Over my career I have examined evidence from murders, assaults, thefts, burglaries, traffic incidents, drugs and re-birthed cars.

I've also worked on a number of hit and run accidents. In these cases I might have to match the paint marks left on the clothing of someone who has been hit by a car to a certain type of car.

I have been involved in cases where there have been a huge number of cars stolen. We work with investigators to decide on which areas of the cars may be critical to test, instead of analysing every part of all the cars. It's a team effort. While we might compare the original paint job with the new ones, the Vehicle Examination Unit will look at the mechanical side of things to decide if the car has been re-birthed.

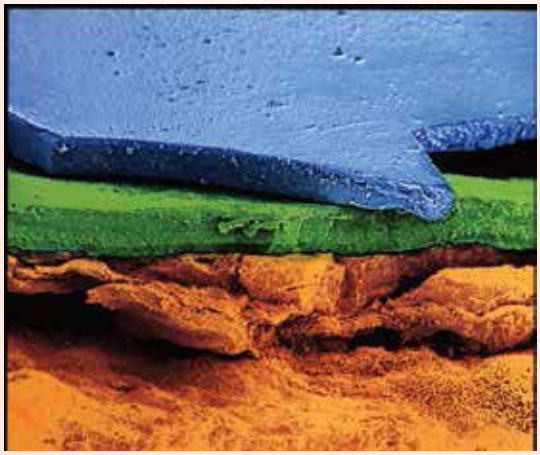

FIGURE 11.43 An electron scanning micrograph of a flake of rusty paintwork; no metal is visible. The blue top layer is a layer of respray paint. It is badly bonded to the original paint, which has three layers of green and orange. The bottom orange crystalline region is rust. This evidence may help to convict a criminal of re-birthing a car.

When evidence comes into the lab, a number of forensic experts from different departments will talk to the person in charge of the case, and then we all work together to decide who needs to provide their expertise.

And he gets to use some high tech gear to do it

Most of our work is connected to microscopes because trace evidence can be very small. Tweezers and scalpels can often be used when recovering evidence.

Many of the more sophisticated instruments we work with require liquid nitrogen to keep them cool. These include infra-red spectrophotometers and a scanning electron microscope. These instruments can help us determine what types of components items contain, and some can also measure their colour.

What would you say to anyone thinking of a career in forensic science?

It's really interesting work, and when you find something you love, then it's not a job. If it is something you really want to do, then aim for it! With a little bit of luck and a lot of study and application, there's no reason why you can't succeed!

Is what you see on TV real?

There have been many TV dramas centred on forensic investigation. Detective work is a fascinating business. But is all we see true to life?

Too much responsibility

In most TV dramas, there are usually one or two detectives doing all the work. They attend the crime scene and seal it off, carry out spot tests and preliminary testing, collect samples, transport them to the lab, analyse the evidence or assist with a postmortem, interview the suspect and make the arrest! TV detectives would have a tough time convincing a court they were not **biased** with so much direct input into the case.

In real life, forensic experts are much more confined to their specialisation and often, the lab. The forensic photographer takes the photos, the fingerprint expert dusts for prints, and the forensic toxicologist looks for evidence of poisons or drugs. Each is a puzzle piece in the evidence that is presented to court, and often each forensic expert may not have knowledge of the whole case.

Speedy results

A lot of the scientific processes carried out by investigators in TV dramas are real to life. For example, the method of gas chromatography is used to separate components of mixtures to detect trace evidence. However, there are many complex, time-consuming experiments that don't make it onto TV. The nature of a TV drama is that the case must be solved within a short time frame, but real life examinations may require numerous tests. For example, if police suspect a person has been poisoned, a toxicologist must carry out many tests for things like pesticides and heavy metals, and then work by a process of elimination.

The tools used by TV detectives are usually realistic, although there have been a few errors. An example was in one recent episode of a TV drama, a character used fictional computer databases. They were able to punch in trace evidence, and match it against records in a few seconds. In real life, this is usually a much longer process.

biased not objective; taking personal experiences and ideologies into account

CASE STUDY: The CSI effect

The CSI effect is the public's interpretation of forensic science, based on popular TV shows. For example, there are concerns that juries are beginning to have unrealistic expectations of forensic scientists during court cases, after watching TV dramas. Another concern is that TV shows are raising awareness among criminals, who are wising up and covering their tracks by taking shell casings from crime scenes, and leaving fewer fingerprints!

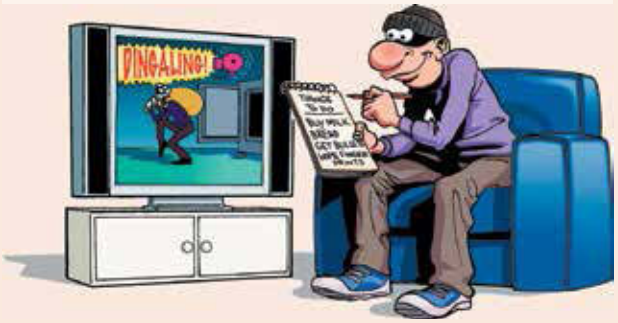

FIGURE 11.44 Do TV shows affect forensic investigations and criminal activity?

ACTIVITY: Real crime TV?

Choose a TV forensic drama, and select an episode. Watch it carefully. Using the information in this chapter, and other resources, pick out as many differences as you can between real life and the TV show. Present your findings to the class through a PowerPoint presentation, explaining what each difference is, and why it exists.

DISCUSSION

Form groups of three or four. In your group discuss why TV forensic dramas are not a true reflection of real-life investigations. Think about time frames and entertainment value.

on Resources

eWorkbook	Mystery in the house (ewbk-6510)
Weblink	How accurate are crime shows on TV?
assesson	Additional automatically marked question sets

11.8 Exercise

learnon

To answer questions online and to receive **immediate feedback** and **sample responses** for every question, go to your learnON title at www.jacplus.com.au.

Select your pathway

LEVEL 1	LEVEL 2	LEVEL 3
Questions 1, 3	Questions 2, 4	Question 5

Remember and understand

1. Name the examination regularly carried out by both TV investigators and real-life scientists.
2. What is the CSI effect?

Apply and analyse

3. Describe four ways in which TV shows may incorrectly display the accuracy of forensic investigations.
4. A report was filed regarding a hit and run. Outline three pieces of evidence that police may acquire to help identify the car involved.

Evaluate and create

5. Using the information in this subtopic, provide a six-sentence summary outlining the life of a forensic investigator.

Fully worked solutions and sample responses are available on your digital formats.

11.9 Forensics and the future

LEARNING INTENTION

At the end of this subtopic you will be able to describe the possible future of forensic technology and how various breakthroughs are changing the way evidence is obtained and analysed.

11.9.1 Forensic technology

Forensic technology has greatly improved in the last century. Modern science has re-opened old cases and solved mysteries that were hundreds of years old. Technology is still advancing quickly, and scientists are now able to investigate the extremely small world through nanotechnology, access a synchrotron in Victoria, and log onto fingerprint scans and DNA databases that match profiles in record time.

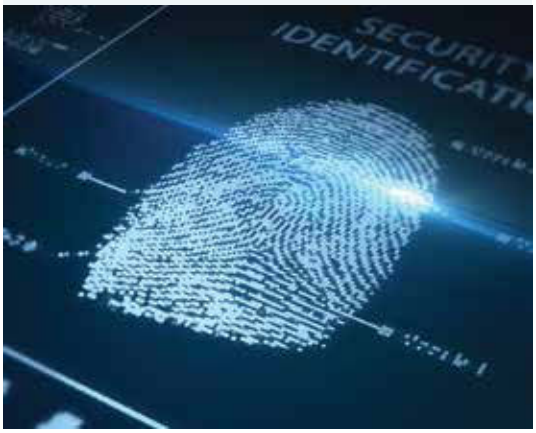

FIGURE 11.45 Forensic technology has come along way in recent years.

11.9.2 Nanotechnology

Nanotechnology is an area of science that is developing across the world. It is the science of extremely small particles — engineering at the atomic and molecular level. Nanotechnology deals with a size scale that is one billionth of a metre. It will enable forensic scientists to analyse the tiniest trace evidence (for example, tiny stains on clothes) for DNA that are still difficult to analyse with current technology.

Nanotechnology will also help scientists develop better tools, such as finer fingerprint powders, so that prints can be revealed on difficult surfaces.

11.9.3 DNA developments

DNA has been one of the biggest breakthroughs in forensic technology in the last three decades. The process of matching DNA profiles is getting faster and less costly, as DNA databases, such as the Australian Government's CrimTrac, continue to expand and connect to each other.

Not only that, DNA profiles can be formed using only minute amounts of DNA. A process known as polymerase chain reaction (PCR), can allow for DNA to be amplified, using as little as a single piece of DNA to make millions of copies in a very short time frame. DNA profiling is no longer being restricted to humans. DNA databases of all main blowflies found in corpses are being developed in Australia, to help entomologists identify maggots and flies faster. The correct identification of flies is crucial to a criminal investigation because each species responds differently to certain environments and temperatures, providing information on what kind of environment a body has been exposed to.

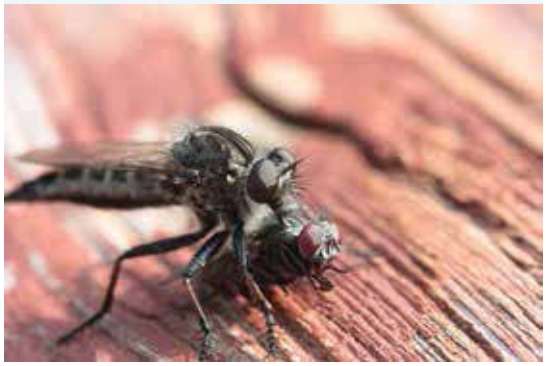

FIGURE 11.46 A larger predatory brown fly feeds on a smaller green fruit fly by puncturing the exoskeleton of the prey and sucking the soft innards out. A DNA analysis of the fly will then show the DNA of itself as well as its prey.

When the DNA of a fly is analysed, it is not just the DNA of the fly that is found. Anything that the fly has ingested is also found. Entomologists are developing techniques in which they can grind up maggots and flies found at a scene, where police suspect a body may once have been, and analyse them for DNA traces, proving whether there was indeed a body or a dead animal present at that scene. Organisms such as maggots, also provide information about when an individual died, which is important to know in forensic investigations.

CASE STUDY: Drugged maggots

In the world of entomology, scientists are developing techniques to examine the presence of drugs in decomposed corpses. Sometimes it is difficult for toxicologists to identify drugs in tissue, but entomologists are looking at ways of analysing maggots found in corpses, for traces of drugs. Maggots consume the drugs in a body when feeding on it and this affects their development. Entomologists are examining these effects to help identify drugged maggots more easily in the future.

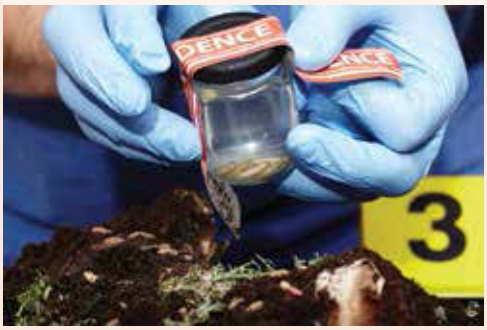

FIGURE 11.47 Maggots provide various evidence in forensics investigations.

ACTIVITY: Writing TV crime

Imagine you are a writer for the television show *CSI: Crime Scene Investigation*. You have been asked to write an episode that focuses on the following crime — a robbery at a school. The producers have asked you to draw storyboards (pictures that are drawn to display what a scene will look like) for the five scenes below. Each scene needs to include labels to indicate the major features, such as the evidence. As an extra challenge, add some dialogue between the characters.

a. The crime scene
b. The forensic investigators collecting evidence at the crime scene
c. Forensic scientists analysing the evidence at a laboratory
d. The dramatic arrest of the suspect
e. A newer technology being used to help solve the crime

11.9.4 An energy boost: The synchrotron

The **synchrotron** is a machine about the size of a football field. There are very few in the world, and Australia's first synchrotron is in Clayton, Victoria. It works by accelerating electrons to almost the speed of light and deflecting them through magnetic fields so they create extremely bright light. The light is then beamed into experimental workstations, one of which will be a forensic lab.

Typical forensic samples are small and complex substances. Because they are a part of the evidence in a case, they must be kept intact. Scientists are able to analyse all types of substances such as bones, gunshot residue and fibres under the intense light, and gain a better understanding of their components. For example, using synchrotron techniques, scientists can identify forgeries and counterfeit money by analysing the colour pigments, or distinguish car paint pigments involved in hit-and-run accidents. Scientists are also able to develop anti-toxins and gain an understanding of complex molecular structures (figure 11.48).

synchrotron a building-sized device that uses electrons accelerated to near the speed of light to produce intense electromagnetic radiation. This is used to produce data that can describe objects as small as a single molecule.

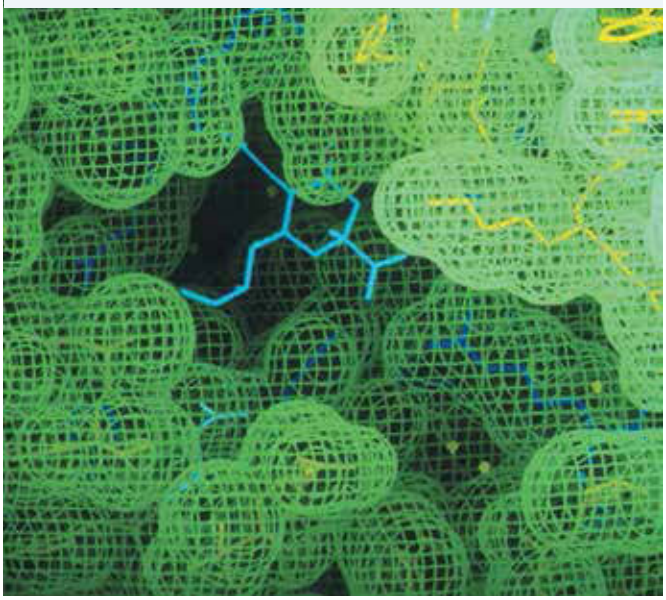

FIGURE 11.48 Images of complex structures like this helped develop the influenza-fighting drug Relenza™. The synchrotron can also be used to develop anti-toxins.

EXTENSION: The parts of a synchrotron

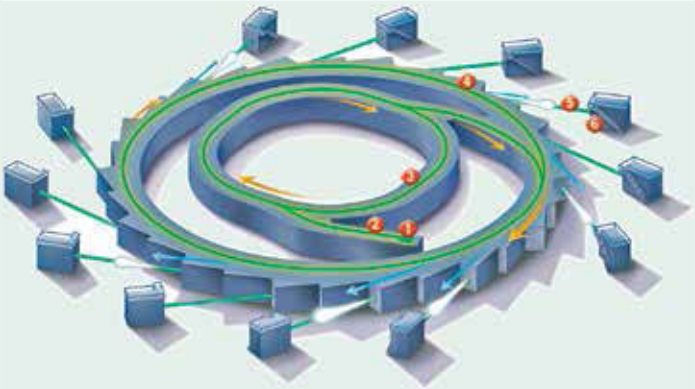

FIGURE 11.49 The components of a synchrotron

1. **Electron gun:** electrons are fired from a highly-charged tungsten filament.
2. **Linac:** the linear accelerator accelerates the electrons to 99.9987% of the speed of light.
3. **Booster ring:** this increases the energy of the electrons.
4. **Storage ring:** electrons are trapped in circular orbits by large magnets that steer them around. The electrons give off electromagnetic radiation as they change direction; this is synchrotron light.
5. **Beamline:** the beams are focused to a specific wavelength needed for the particular research going on.
6. **Experiment station:** there are many of these positioned around the synchrotron, in which different samples can be analysed by different teams of scientists.

electron gun a part of a synchrotron that allows electrons to be fired from a highly-charged tungsten filament

linac the linear accelerator in a synchrotron that accelerates the electrons to 99.9987% of the speed of light

booster ring a part of a synchrotron that increases the energy of the electrons

storage ring a part of a synchrotron where electrons are trapped in circular orbits by large magnets that steer them around

beamline a part of a synchrotron that directs radiation through a monochromator and into an experimental station

experiment station areas positioned around a synchrotron, in which different samples can be analysed by different teams of scientists

on Resources

Weblinks Nanotechnology and forensics
The Australian Synchrotron

assesson Additional automatically marked question sets

11.9 Exercise

learnon

To answer questions online and to receive **immediate feedback** and **sample responses** for every question, go to your learnON title at www.jacplus.com.au.

Select your pathway

LEVEL 1	LEVEL 2	LEVEL 3
Questions 1, 2	Questions 3, 4	Questions 5, 6

Remember and understand

1. MC At which two levels does nanotechnology operate?
   A. Nano and molecular
   B. Micro and nano
   C. Atomic and molecular
   D. Nano and atomic
2. What is the name of the Australian government's DNA database?
3. Which part of a synchrotron produces the electrons?

Apply and analyse

4. What benefits will the synchrotron provide to forensic science?
5. Describe how a national DNA database would assist forensic investigators. Provide three clear examples of this.

Evaluate and create

6. SIS Research other scientific disciplines such as medicine and archaeology. Can you think of other ways the synchrotron might be beneficial to forensic science in the future? Create a report summarising your findings.

Fully worked solutions and sample responses are available on your digital formats.

11.10 Review

Access your topic review eWorkbooks

Topic review Level 1	Topic review Level 2	Topic review Level 3
ewbk-6514	ewbk-6516	ewbk-6518

on Resources

11.10.1 Summary

Who knows who dunnit?

- Two types of forensic investigators exist: police officers who are trained to collect certain types of evidence at a crime scene (for example, fingerprint and ballistics experts, and photographers); and forensic scientists.
- There are many types of forensic scientists, all of whom specialise in different areas. Examples include forensic biologists, chemists, odontologists and psychologists.

Forensic toolbox

- The modern forensic toolbox is sophisticated and complex. Crime laboratories were set up around the world in the 1920s, and this meant a more controlled environment was required when collecting evidence.

Discovering the truth through forensics

- Developments in forensic technology, such as DNA technology, have helped to solve some old mysteries or cold cases, or re-open old cases that were hundreds of years old.

Clues from blood

- Blood left at a crime scene can give scientists and detectives valuable information. Bloodstains can tell an investigator who was at the crime scene and what might have happened. Saliva and dead skin cells can also be traced back to an innocent bystander or a suspect.

Clues in hair, fibres and tracks

- Strands of hair or fibres from clothes, furniture and carpets can provide strong evidence that a suspect has been at a crime scene. Even the most careful criminals can't stop microscopic fibres sticking to their shoes. They may not realise that they have left a single strand of hair behind at a crime scene. Many hairs and fibres look the same, until they are examined under a microscope.

Life as a forensic scientist

- The job of a forensic scientist may also involve coordinating research and innovation.

Forensics and the future

- Technology is still advancing quickly, and soon scientists will be able to investigate the extremely small world through nanotechnology, access a synchrotron in Victoria, and log onto fingerprint scans and DNA databases that match profiles in record time.

11.10.2 Key terms

accelerants a substance that spreads fire easily
anthropologists people who are experts in humans and human remains
arson the criminal act of deliberately setting fire to property
assailant someone who physically attacks another person
beamline a part of a synchrotron that directs radiation through a monochromator and into an experimental station
biased not objective; taking personal experiences and ideologies into account
biologists scientists who study the science of life

booster ring a part of a synchrotron that increases the energy of the electrons
botanists scientists who study the life of plants
chemists scientists who study the atoms and molecules that make up all substances
civil court a court that handles legal disputes, not crimes
coarseness roughness
comparison microscope a microscope that allows two samples to be viewed simultaneously
compensation money that is awarded to someone in recognition of loss or injury
counterfeit an imitation or fake replica of money or a document
cuticle the outer layer of hair
DNA a substance found in all living things that contains genetic information
engineering the field of science and technology that applies scientific principles to design and build structures
electron gun a part of a synchrotron that allows electrons to be fired from a highly-charged tungsten filament
entomologist a person who studies insects
evidence facts or information that can be examined to determine whether a proposition is true
experiment station areas positioned around a synchrotron, in which different samples can be analysed by different teams of scientists
fibres a thread that makes up a material such as a piece of clothing
genetics the study of genes
latent fingerprints fingerprints that are invisible to the human eye
liability an obligation, responsibility, hindrance or something that causes a disadvantage
linac the linear accelerator in a synchrotron that accelerates the electrons to 99.9987% of the speed of light
odontologists scientists who study the structure and diseases of teeth
partial prints a small and incomplete section of a full fingerprint
patent fingerprints fingerprints that leave a visible mark on a surface
pathologists people who study the causes and effects of diseases, examining samples for diagnostic or forensic purposes
psychiatrists psychologists that are also qualified medical doctors
psychology the systematic study of thoughts, feelings and behaviours
speedometer the instrument that displays the speed of a vehicle such as a car or truck
storage ring a part of a synchrotron where electrons are trapped in circular orbits by large magnets that steer them around
suspects people who are thought to be guilty of a crime
synchrotron a building-sized device that uses electrons accelerated to near the speed of light to produce intense electromagnetic radiation. This is used to produce data that can describe objects as small as a single molecule.
ultraviolet light light that is invisible to the human eye but can be used to make certain substances glow

on Resources

Digital document	Key terms glossary (doc-35051)
eWorkbooks	Study checklist (ewbk-6520) Literacy builder (ewbk-6521) Crossword (ewbk-6523) Word search (ewbk-6525)
Practical investigation eLogbook	Forensics Practical investigation eLogbook (elog-0735)

11.10 Exercise

learnON

To answer questions online and receive **immediate feedback** and **sample responses** for every question, go to your learnON title at www.jacplus.com.au.

Select your pathway

LEVEL 1	LEVEL 2	LEVEL 3
Questions	Questions	Questions
1, 2, 4, 5, 8, 14, 15, 20	3, 6, 9, 11, 12, 16, 17, 21, 23, 26	7, 10, 13, 18, 19, 22, 24, 25, 27

Remember and understand

1. How does a forensic psychiatrist differ from a forensic psychologist?
2. True or false? A polygraph does not provide conclusive evidence of a suspect's guilt or innocence.
3. a. Why is a notebook an essential tool for a forensic investigation?
   b. Explain why gloves are required.
   c. What are three possible uses for the putty found in a forensics kit?
   d. Why are tweezers used to collect some types of evidence?
   e. How is fingerprint evidence collected?
4. MC DNA evidence would be most useful for:
   A. a forensic chemist
   B. a forensic biologist
   C. a forensic odontologist
   D. a forensic entomologist.
5. MC What is orthotolidine used for?
   A. To identify the presence of fibres
   B. To identify the presence of blood
   C. To analyse DNA
   D. To analyse hair follicles
6. MC An arc is a blood spatter that forms when:
   A. the attacker pulls a knife out
   B. a knife enters a victim
   C. a victim pulls away from an impact
   D. blood from the victim pools.
7. MC Which of the following is **not** an advantage of using a synchrotron for forensic analysis of evidence?
   A. Used primarily for microscope evidence
   B. Evidence remains intact
   C. Provides highly detailed analysis
   D. Can analyse colour pigments
8. The following evidence is collected from a crime scene. Which types of forensic scientist would investigate the:
   a. blood-spattered shoe
   b. bullet shell
   c. toxic liquid
   d. unknown victim
   e. computer?
9. During an investigation, why is it important to interview witnesses to the crime?
10. Why would it be important for a forensic entomologist to know the ambient temperature of the location in which a decomposing body was found?
11. DNA evidence can be used to exonerate a convicted person of a crime. What does this statement mean?

Apply and analyse

12. Bullet exit holes are often larger than the entry holes. Explain why this occurs.
13. If someone said to you, 'It is important for a forensic anthropologist to work closely with a forensic odontologist', would you agree or disagree? Give reasons for your response.

14. It is a dark, murky London night and you are assisting Sherlock Holmes during his investigation of a crime. He has asked you to use the Bertillon method to record a suspect's details.
    a. Name three physical measurements you would record.
    b. Explain why each of the measurements is important.
    c. What are the flaws in using the Bertillon method?
15.

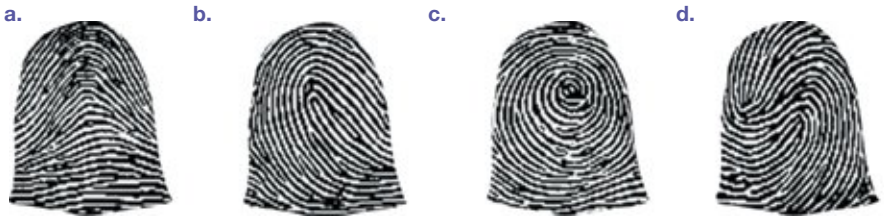

Identify the fingerprints below as loop, whorl, arch or composite.

16. Are there any other methods, apart from the polygraph, that could be used to determine whether someone was lying during an investigation? Describe these methods.
17. In the Lindy Chamberlain case, scientific evidence did not initially provide accurate information. Explain why comparing evidence is important in all scientific experiments.
18. If a victim and a suspect were both injured and left type AB blood at a crime scene, how would you determine whose blood was whose?
19. Create a visual summary outlining the details that blood evidence from a crime can provide to forensic investigators. Think about pools of blood, drips of blood, spatters of blood and so on.
20.

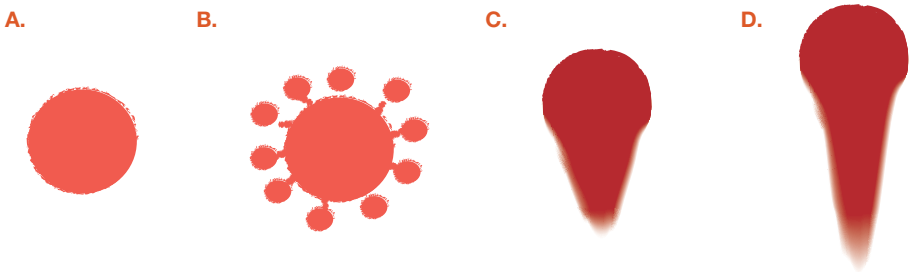

MC Which of the following blood spatters could be made by a droplet of blood:
    a. falling perpendicularly from a great height
    b. impacting at an angle?

21. Describe an example of the CSI effect.
22. Why has a DNA database been developed for the types of blowflies found in corpses?
23. Crime investigation TV shows may reduce the number of criminals who are caught. Explain why this statement may be correct.

Evaluate and create

24. A criminal found a lost cheque for $10 and decided to write in three extra zeros and the word 'thousand'. He used a blue pen, the same colour as the original writing on the cheque. When he took the cheque to the bank, the teller became suspicious and called the police.
    a. What steps would a forensic scientist use to prove that a different pen had been used to change the cheque?
    b. What other evidence could be obtained to prove that the criminal had written on the cheque?

25. a.

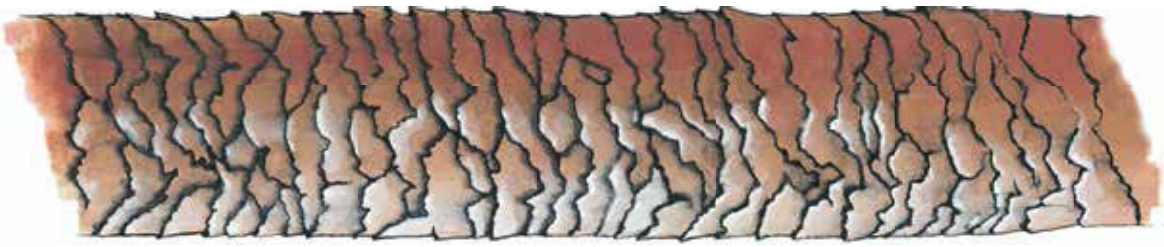

Could this fibre in the figure provided be from an animal or from a plant source? Write down the features that would help you decide. List three different possible sources of this fibre that could be found at a crime scene.
    b. What types of further investigation might be necessary to determine the source of the fibre?

26. Some people are worried about the use of DNA databases.
    a. What is a DNA database?
    b. A database could be used to identify criminals more easily in the future. What other applications could the database be used for? (Think beyond investigations of crime.)
    c. Why could the DNA database cause concern among the community? Justify your response.
27.

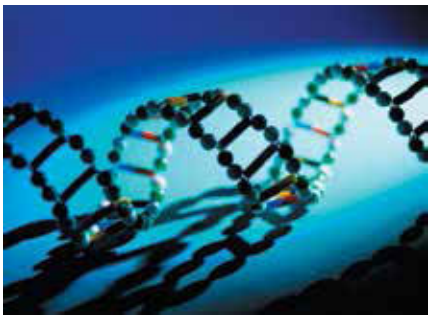

Consider all of the forensic techniques and tools you have looked at during this topic. Choose one tool or technique to research and write a summary to explain how this tool or technique could be improved in the future.

Fully worked solutions and sample responses are available on your digital formats.

on Resources

eWorkbook Reflection (ewbk-3038)

teachon

Test maker
Create customised assessments from our extensive range of questions, including teacher-quarantined questions. Access the assignments section in learnON to begin creating and assigning assessments to students.

RESOURCE SUMMARY

on Resources

Below is a full list of **rich resources** available online for this topic. These resources are designed to bring ideas to life, to promote deep and lasting learning and to support the different learning needs of each individual.

11.1 Overview

eWorkbooks
- Forensics eWorkbook (ewbk-6494)
- Student learning matrix (ewbk-6527)
- Starter activity (ewbk-6528)

Video eLesson
- How a gun fires bullets in slow motion (eles-4218)

Practical investigation eLogbooks
- Forensics Practical investigation eLogbook (elog-0735)
- Investigation F.1: Recreating a crime scene (elog-0723)

11.2 *The Forensic Herald*

eWorkbook
- How observant are you? (ewbk-6496)

11.3 Who knows who dunnit?

eWorkbook
- Forensic scientists (ewbk-6498)

11.4 Forensic toolkit

eWorkbook
- Forensic toolkits (ewbk-6502)

Video eLesson
- Creating a rolling fingerprint (eles-4219)

Practical investigation eLogbooks
- Investigation F.2: Are you a loop, arch, whorl or composite? (elog-0725)
- Investigation F.3: Exploring UV light (elog-0727)

11.5 Discovering the truth through forensics

eWorkbook
- Using DNA evidence to solve crimes (ewbk-6504)

Video eLesson
- Comparing and matching DNA profiles (eles-4220)

Weblink
- The story of Lindy Chamberlain — 40 years on

11.6 Clues from blood

eWorkbook
- Evidence from blood (ewbk-6506)

Practical investigation eLogbook
- Investigation F.4: Exploring blood splatters (elog-0729)

Weblink
- Australian Police — Bloodstain pattern analysis

11.7 Clues in hair, fibres and tracks

eWorkbooks
- Exploring fibres, hair and tracks (ewbk-6508)
- Read my lips (ewbk-6500)

Practical investigation eLogbooks
- Investigation F.5: Comparing animal and human hair (elog-0731)
- Investigation F.6: Analysing shoe prints (elog-0733)

Weblink
- Different evidence used in forensics

11.8 Life as a forensic scientist

eWorkbook
- Mystery in the house (ewbk-6510)

Weblink
- How accurate are crime shows on TV?

11.9 Forensics and the future

Weblinks
- Nanotechnology and forensics
- The Australian Synchrotron

11.10 Review

Digital document
- Key terms glossary (doc-35051)

eWorkbooks
- Topic review Level 1 (ewbk-6514)
- Topic review Level 2 (ewbk-6516)
- Topic review Level 3 (ewbk-6518)
- Study checklist (ewbk-6520)
- Literacy builder (ewbk-6521)
- Crossword (ewbk-6523)
- Word search (ewbk-6525)
- Reflection (ewbk-3038)

Practical investigation eLogbook
- Forensics Practical investigation eLogbook (elog-0735)

To access these online resources, log on to **www.jacplus.com.au**.

GLOSSARY

absolute age number of years since the formation of a rock or fossil
absolute dating determining the age of a fossil and the rock in which it is found using the remaining amount of unchanged radioactive carbon
absolute magnitude actual brightness of a star
absolute referencing used in a spreadsheet when a cell address in the formula remains constant, no matter where it is copied to
absolute zero temperature at which the particles that make up an object or substance have no kinetic energy, approximately –273.15 °C
acceleration rate of change in velocity
accurate an experimental measurement that is close to a known value
acid rain rainwater, snow or fog that contains dissolved chemicals that make it acidic
action a force
activity series a classification of metals in decreasing order of reactivity
adaptation a feature that aids in the survival of an organism
adaptive radiation when divergent evolution of one species results in the formation of many species that are adapted to a variety of environments
alkali metals very reactive metals in group 1 of the periodic table
alkaline earth metals reactive metals in group 2 of the periodic table
alleles alternate forms of a gene for a particular characteristic
allopatric a type of speciation where populations are separated by a geographical barrier
alloy a mixture of several metals or a mixture of a metal and a non-metal
amino acid an organic compound that forms the building blocks of proteins
amniocentesis a type of prenatal screening in which a sample is collected from the amniotic fluid around a fetus
amylase enzyme in saliva that breaks down starch into sugar
analogous structures body structures that perform a similar function but may not have a similar basic structure
analyse examine methodically and in detail to answer a question or solve a problem
angiosperms plants that have flowers and produce seeds
anions atoms that have gained electrons to become negatively charged ions
apparent magnitude brightness of a star as seen from Earth
aqueous solution solution in which water is the solvent
argument value that a function in a spreadsheet will operate on
artificial selection the process in which humans breed animals or plants in such a way to increase the proportion of desired traits
asexual reproduction reproduction that does not involve fusion of sex cells (gametes)
atmosphere the layer of gases around the Earth
atomic number the number of protons in the nucleus of an atom
atoms very small particles that make up all things
autosomes non-sex chromosomes
average speed total distance travelled divided by time taken
beliefs feelings or mental acceptance that things are true or real
biased inclined towards a preference or prejudice
Big Bang theory a theory which states that the universe began about 15 billion years ago with the explosive expansion of a singularity
Big Chill theory a theory which proposes that the expansion of the universe will continue indefinitely until stars use up their fuel and burn out
Big Crunch theory a theory which proposes that the universe will snap back on itself resulting in another singularity
Big Rip theory a theory which proposes that the universe will rip itself apart due to accelerating expansion
binomial system of nomenclature system devised by Carolus Linnaeus giving organisms two names, the genus and another specific name

biodiversity total variety of living things on Earth
biofuels fuels manufactured from plant or animal material
biogas gas made from plant or animal waste
biogeography geographical distribution of species
bioinformatics the science of analysing biological data through computers, particularly around genomics and molecular genetics
biomass material produced by living organisms
biomes regions of the Earth divided according to dominant vegetation type
biosphere the life-support system of the Earth, containing the atmosphere, lithosphere, hydrosphere and biota
biota the living things within a region or geological period
black hole the remains of a star, which forms when the force of gravity of a large neutron star is so great that not even light can escape
blog a personal website or web page where an individual can upload documents, diagrams, photos and short videos
blueshift shift of lines of a spectral pattern towards the blue end when a light source is moving rapidly towards the observer
bonding electrons shared electrons holding two atoms together
brittle breaks easily into many pieces
calibration the process whereby a measuring instrument is restored to accuracy
carbon dating a radiometric dating technique that uses an isotope of carbon-14 to determine the absolute age of fossils
carrier an individual heterozygous for a characteristic who does not display the recessive trait
catalase enzyme in the liver involved in the breakdown of hydrogen peroxide, a toxic waste product from cells in the body
catalyst chemical that speeds up reactions but is not consumed in the reaction
catastrophism the theory that the Earth was changed only by sudden catastrophes rather than evolutionary processes
cations atoms that have lost electrons to become positively charged ions
cell the smallest unit of life and the building blocks of living things
cellular respiration the chemical reaction involving oxygen that moves the energy in glucose into the compound ATP
centromere a section of a chromosome that links sister chromatids
char become coated with black carbon when heated
Chargaff's rule a rule that states the pairing of adenine with thymine and cytosine with guanine
chemical potential energy energy present in all substances as a result of the electrical forces that hold atoms together
chlorophyll the green-coloured chemical in plants that absorbs the light energy used in photosynthesis
chloroplasts membrane-bound organelles which are the site of photosynthesis
chorionic villus sampling (CVS) a type of prenatal screening in which tissue from the chorion is tested during pregnancy
chromatid one identical half of a replicated chromosome
chromosomes tiny thread-like structures inside the nucleus of a cell that contain the DNA that carries genetic information
climate sensitivity the measure of temperature change in the climate, dependent on the amount of carbon dioxide released into the atmosphere
clones genetically identical copies
co-polymer polymer in which two different monomers alternate
coal a sedimentary rock formed from dead plants and animals that were buried before rotting completely
codon sequence of three bases in mRNA that codes for a particular amino acid
coevolution the process in which two species evolve in partnership so that they depend on each other
combination reactions chemical reaction in which two substances, usually elements, combine to form a compound
combustion reactions chemical reaction in which a substance reacts with oxygen and heat is released
comparative anatomy exploring similarities and differences in the anatomical structures of various species
comparative embryology exploring similarities and differences between embryos of various species

complementary base pairs in DNA, specific base pairs will form between the nitrogenous bases adenine (A) and thymine (T) and between the bases cytosine (C) and guanine (G)
complete dominance a type of inheritance where traits are either dominant or recessive
conductors materials that allow electric charge to flow through them
constellations groups of stars that were given a particular name because of the shape the stars seem to form in the sky when viewed from Earth
continental drift the theory that the continents of Earth have moved to different locations over time
control an experimental set-up in which the independent variable is not applied
controlled variables the conditions that must be kept the same throughout an experiment
convection currents process of heat transfer in gases and liquids in which lighter and hotter materials rise, and cooler and denser materials sink
convergent evolution tendency of unrelated organisms to acquire similar structures due to similar environmental pressures
corrosion chemical reactions that wear away a metal
cosmology the study of the beginning and end of the universe
covalent bond a shared pair of electrons holding two atoms together
covalent compounds compounds in which the atoms are held together by covalent bonds
crossing over exchange of alleles between maternal and paternal chromosomes
crosslinks chemical bonds formed between polymer chains
crumple zones zones in motor vehicles that are deliberately designed to crumple, absorbing and spreading much of the energy transferred to the vehicle during collision
cytogenetics the study of heredity at a cellular level, focusing on cellular components such as chromosomes
dangerous goods chemicals that could be dangerous to people, property or the environment
dark energy a theoretical form of energy that may exist throughout the universe
deceleration a decrease in speed or velocity, where acceleration is in the opposite direction to velocity
decomposition reactions chemical reactions in which one single compound breaks down into two or more simpler chemicals
deforestation the process of clearing trees to convert the land for other uses
deoxyribonucleic acid (DNA) a substance found in all living things that contains its genetic information
deoxyribose the sugar in the nucleotides that make up DNA
dependent variable a variable that you measure that can be influenced by changes to the independent variable
desertification the process in which fertile regions become more dry and arid
diploid the possession of two copies of each chromosome in a cell
displacement the change in position of an object (from the start to end position)
displacement reactions chemical reactions in which a less reactive element in a reactant is replaced by a more reactive element; also chemical reactions involving the transfer of electrons from the atoms of a more reactive metal to the ions of a less reactive metal
divergent evolution when a population is divided into two or more new populations that are prevented from interbreeding
DNA hybridisation a technique that can be used to compare the DNA in different species to determine how closely related they are
DNA ligase an enzyme that joins DNA fragments together
DNA replication process that results in DNA making a precise copy of itself
Doha Amendment change made to the Kyoto Protocol that added new carbon emission targets
dominant a trait (phenotype) that requires only one allele to be present for its expression in a heterozygote
Doppler effect observed change in frequency of a wave when the wave source and observer are moving in relation to each other
double covalent bond a covalent bond involving the sharing of two pairs of electrons
ductile capable of being drawn into wires or threads; a property of most metals
duet rule the tendency of elements that only contain electrons in shell 1 to gain electrons to have two
duty moral obligation or responsibility
ecliptic the path that the sun traces in the sky during the year
ecosystem community of living things that interact with each other and with the environment in which they live

efficiency the fraction of energy supplied to a device as useful energy
elastic potential energy the potential energy stored in a stretched or compressed object or substance
electric cell battery where electrons are transferred from one reactant to another through the wires that make up the electric circuit
electrical potential energy energy present in objects or groups of objects in which positively and negatively charged particles are separated
electrolysis passing an electric current through the molten ore or liquid
electromagnetic radiation waves produced by the acceleration of an electric charge and that have an electric field and a magnetic field at right angles to each other
electron very light, negatively charged particle inside an atom that moves around the central nucleus
electron configuration an ordered list of the number of electrons in each electron shell, from inner (low energy) to outer (higher energy) shells
electron dot diagrams diagrams using dots to represent the electrons in the outer shell of atoms and to show the bonds between atoms in molecules
electron shell diagram a diagram showing electrons in their shells around the nucleus of an atom
electron transfer movement of electrons from one atom, ion or molecule to another
electrostatic attraction the attraction between two oppositely charged bodies
electrovalency the number of positive or negative charges on an ion
elements pure substances made up of only one type of atom
emigration a type of gene flow in which an individual leaves a population
endosymbiosis a process that describes the evolutionary origin of mitochondria and chloroplasts within eukaryotic cells
endosymbiotic theory a theory that can be used to describe the evolutionary origin of mitochondria and chloroplasts in eukaryotic cells
energy the capacity of an object or a substance to do work
enhanced greenhouse effect an intensification of the greenhouse effect caused by an increase in greenhouse gases in the atmosphere
enzymes biological catalysts that speed up reactions
epigenetics the study of the effect of the environment on the expression of genes
equation statement describing a chemical reaction, with the reactants on the left and the products on the right separated by an arrow
eras divisions of geological time defined by specific events in the Earth's history, divided into periods
ethanol the common drinking alcohol with molecules containing two carbon atoms
ethics the system of moral principles on the basis of which people, communities and nations make decisions about what is right or wrong
eukaryotic cells cells that possess membrane-bound organelles such as a nucleus and mitochondria; e.g. animals, plants, fungi and protoctistans
evolution the process in which traits in species gradually change over successive generations
excited state the highest energy state of an atom, in which electrons jump to a higher shell
extinction complete loss of a species when the last organism of the species dies
fair testing a method for determining an answer to a problem without favouring any particular outcome
falsification a credible hypothesis or theory should be able to be tested to be potentially disproved or contradicted by evidence
fault a break in a rock structure causing a sliding movement of the rocks along the break
fermentation a chemical process in which the glucose is broken down to ethanol by the action of yeast
fertilisation penetration of the ovum by a sperm
flame test a type of test in which an element is heated so the atom moves from a ground state to an excited state, and releases coloured light as the electrons fall back down
fold a layer of rock bent into a curved shape, which occurs when rocks are under pressure from both sides
force a push, pull or twist applied to one object by another, measured in newtons (N)
fossil fuels substances such as coal, oil and natural gas that have formed from the remains of ancient organisms
fossils evidence of life in the past

fraction part of a mixture
fractional distillation distillation of a mixture of substances with different boiling points
frequency the number of waves or pulses passing a single location in one second
functions common type of calculation built into spreadsheets
galaxies very large groups of stars and dust held together by gravity
galvanised describes a metal coated with a more reactive metal that will corrode first, preventing metal from corroding
gametes reproductive or sex cells such as sperm or ova
gel electrophoresis a technique used to separate molecules based on their size through an agarose gel
gene segment of a DNA molecule with a coded set of instructions in its base sequence for a specific protein product; when expressed, may determine the characteristics of an organism
gene flow the movement of individuals and their alleles between populations
gene pool the total genetic information of a population, usually expressed in terms of allele frequency
gene therapy altering genes with the intention to treat or prevent disease
genetic diversity variation in genes between members of the same species
genetic drift changes in allele frequency due to chance events such as floods and fires
genetic engineering one type of biotechnology that involves working with DNA
genetic engineers scientists who use special tools to cut, join, copy and separate DNA
genetic genealogy the use of DNA along with other genealogical tests to infer relatedness between individuals
genetic modification the technique of modifying the genome of an organism
genetically modified organism a organism where the genome has been altered
genetics study of inheritance
genome the complete set of genes present in a cell or organism
genome maps maps that describe the order and spacing of genes on each chromosome
genomics the study of genomes
genotype genetic instructions (contained in DNA) inherited from parents at a particular gene locus
geosequestration the process that involves separating carbon dioxide from other flue gases, compressing it and piping it to a suitable site
global positioning system (GPS) device that uses radio signals from satellites orbiting the Earth to accurately map the position of a vehicle or individual
global warming the observed rise in the average near-surface temperature of the Earth
goal something that you want to achieve
Gondwana one of the continents formed when Pangaea broke up, part of which became Australia
gradualism the theory that suggests the Earth's geological features were due to the cumulative product of slow but continuous processes
gravitational potential energy energy stored due to the height of an object above a base level
greenhouse effect a natural effect of the Earth's atmosphere trapping heat, which keeps the Earth's temperature stable
greenhouse gases gases found in the atmosphere that contribute to the greenhouse effect, trapping the Sun's heat
ground state the lowest energy state of an atom
groups columns of the periodic table containing elements with similar properties
gymnosperms plants that produce seeds in woody cones
half-life time taken for half the radioactive atoms in a sample to decay; that is, change into atoms of a different element
halogens non-metal elements in group 17 of the periodic table
haploid the possession of one copy of each chromosome in a cell
hazardous substances chemicals that have an effect on human health
heterozygous a genotype in which the two alleles are different
holobiont a host and their associated microbiota
hologenome the sum of genetic information of a host and its microbiota
homologous chromosomes with matching centromeres, gene locations, sizes and banding patterns
homologous structures body structures that can perform a different function but have a similar structure due to their evolutionary origin

homology similar characteristics that result from common ancestry
homozygous a genotype in which the two alleles are identical
homozygous dominant a genotype where both alleles for the dominant trait are present
homozygous recessive a genotype where both alleles for the recessive trait are present
human error mistakes made by the person performing the investigation
hydrocarbons compounds containing only carbon and hydrogen
hydrosphere Earth's water from the surface, underground and air
ice cores samples of ice extracted from ice sheets containing a build-up of dust, gases and other substances trapped over time
immigration a type of gene flow in which an individual enters a population
independent variable a variable that is deliberately changed during an experiment
induced mutation a mutation of DNA in which the cause can be identified
inductionism a theory stating that with enough evidence, scientific theories can become universal laws
inertia property of objects that makes them resist changes in their motion
infra-red radiation invisible radiation emitted by all warm objects
inheritance genetic transmission of characteristics from parents to offspring
instantaneous speed speed at any particular instant of time
introduced species a species not native to an ecosystem brought in from another ecosystem
ionic bond an attractive force between ions with opposite electrical charge
ionic compounds compounds containing positive and negative ions held together by the electrostatic force
ions atoms that have lost or gained electrons and carry an electrical charge
isotopes atoms of the same element that differ in the number of neutrons in the nucleus
judgements opinions formed after considering available information
karyotype an image that orders chromosomes based on their size
kinetic energy energy due to the motion of an object
kinetochore a region on a chromosome associated with cell division
kleptoplasts captured plastids
kleptoplasty a process in which one organism captures the plastids from another organism and integrates them into its cellular structure
Kyoto Protocol an international agreement with the goal of reducing the amount of greenhouse gases produced by industrialised nations
landfills areas set aside for the dumping of rubbish
lattice a structure in which particles are bonded to each other to form crystal structures
Laurasia one of the continents formed when Pangaea broke up
Law of Conservation of Energy law that states that energy cannot be created or destroyed
light gates gates used to measure the speed of an object using a timer and a detector
light-year the distance travelled by light in one year
linkage analysis use of markers to scan the genome and map genes on chromosomes
lithosphere the outermost layer of the Earth; includes the crust and uppermost part of the mantle
locus position occupied by a gene on a chromosome
logbook a complete record of an investigation from the time a search for a topic is started
lustre the shiny appearance of many metals
magnetic field area where a magnetic force is experienced
magnitude size
main sequence area on the Hertzsprung–Russell where the majority of stars are plotted that produce energy by fusing hydrogen to form helium
malleable able to be beaten, bent or flattened into shape
mass the amount of matter in an object
mass number the number of protons and neutrons in the nucleus of an atom
maternal chromosomes chromosomes from the ovum
meiosis cell division process that results in new cells with half the number of chromosomes of the original cell
meniscus the curve seen at the top of a liquid in response to its container

messenger RNA (mRNA) single-stranded RNA transcribed from a DNA template that then carries the genetic to a ribosome to be translated into a protein
metagenomics technology that combines DNA sequencing with molecular and computational biology
metalloids elements that have features of both metals and non-metals
metals elements that conduct heat and electricity and are shiny solids that can be made into thin wires and sheets
Milky Way galaxy that includes our Sun as well as 200–400 billion other stars
mineral ores rocks mined to obtain a metal or other chemical within them
mitochondria membrane-bound organelles where cellular respiration occurs
mitosis cell division process that results in new genetically identical cells with the same number of chromosomes as the original cell
molecular biology the study of the structure and composition of molecules within a cell
molecular clock a technique that uses known mutation rates of biomolecules to determine the time two species diverged
molecular formula a shorthand statement of the elements in a molecule showing the relative number of atoms of each kind of element
molecular genetics study of genetics at a molecular level
molecular ions groups of atoms that have an overall charge and are treated as an entity; e.g. OH^-, SO_4^{2-}, NH_4^+
molecules small particles of a chemical substance consisting of one or more types of atoms
monohybrid ratio the 3:1 ratio of a particular characteristic for offspring produced by heterozygous parents, controlled by autosomal complete dominant inheritance
monomers molecules that are the building blocks of larger molecules known as polymers; usually contain carbon and hydrogen, and sometimes other elements
monosomy a condition where there is only one copy of a particular chromosome instead of two
Montreal Protocol an international agreement with the goal of reducing and eliminating the use of substances such as CFCs that contribute to the depletion of the ozone layer
mutagen agent or factor that can induce or increase the rate of mutations
mutation change to DNA sequence, at the gene or chromosomal level
natural selection process in which organisms better adapted for an environment are more likely to pass on their genes to the next generation
nebulae clouds of dust and gas that may be pulled together by gravity and heat up to form a star
need something that you require
net force the net (total or resultant) force of two or more forces acting on an object
network lattice a lattice in which each atom is covalently bonded to adjacent atoms
neutralisation reaction between an acid and a base
neutron uncharged particle found in the nucleus of an atom
neutron star extremely dense remnants of a supernova in which protons and electrons in atoms are fused to form neutrons
newton unit of force defined as the force required to provide a mass of 1 kg with an acceleration of 1 m/s^2
Newton's First Law of Motion law that states that an object remains at rest or continues to move with the same speed in the same direction unless acted on by an outside, unbalanced force
Newton's Second Law of Motion law that states that the acceleration of an object is equal to the total force on the object divided by its mass
Newton's Third Law of Motion law that states that for every action, there is an equal and opposite reaction
nitrogenous base a component of nucleotides that may be one of adenine, thymine, guanine, cytosine or uracil
noble gases elements in the last column of the periodic table that are unreactive
non-bonding pairs electron pairs not involved in covalent bonding (also known as lone pairs)
non-metals elements that do not conduct electricity or heat and usually have a lower boiling and melting point than metals
nuclear energy the energy stored at the centre of atoms, the tiny particles that make up all substances
nuclear fusion joining together of the nuclei of lighter elements to form another element, with the release of energy
nuclear reactions reactions involving the breaking of bonds between the particles (protons and neutrons) inside the nuclei of atoms
nucleic acids molecules composed of building blocks called nucleotides, which are linked together in a chain

nucleotides compounds (DNA building blocks) containing a sugar part (deoxyribose or ribose), a phosphate part and a nitrogen-containing base that varies
nucleus the central part of an atom, made up of protons and neutrons; also the structure inside a cell that contains DNA and acts as the control centre for the cell
nylon a group of polymers called polyamides used in clothing
octet rule the tendency of atoms to gain or lose electrons to have eight in their outer shell
opinions personal views or judgements about something
ova female reproductive cells or eggs
oxidation chemical reaction involving the loss of electrons by a substance
ozone layer a layer in the stratosphere, about 25 km above Earth, that has high concentrations of ozone gas
palaeoclimate the climate at a specific point in geological history
palaeontology study of organisms of the geological past as represented by their fossil remains
Pangaea a giant continent that existed 200 million years ago and broke into two parts called Laurasia and Gondwana
paradigms generally accepted perspectives, ideas or theories at a particular time
paralanguage non-verbal parts of communication; for example, the way something is said, rather than the words that are used
parallax apparent movement of close stars against the background of distant stars when viewed from different positions around the Earth's orbit
parallax error the effect where the position or direction of an object appears to differ when viewed from a different position
Paris Agreement an agreement between nations to reduce the global average temperature increase
paternal chromosomes chromosomes carried in the sperm
pedigree chart diagram showing the family tree and a particular inherited characteristic for family members
peer-reviewed evaluated scientifically, academically, or professionally worked by others working in the same field
periodic law elements with similar properties occur at regular intervals when all elements are listed in order of atomic weight
periodic table the table listing all known elements, grouped according to their properties and in order of the number of protons in their nucleus
periods rows of elements on the periodic table; also subdivisions of geological time, divided into epochs
permafrost ground that is frozen for at least two continuous years
phenotype characteristics or traits expressed by an organism
photochromic describes lenses made from glass that darkens in bright light
photosynthesis food-making process in plants that takes place in chloroplasts, and uses carbon dioxide, water and energy from the Sun
phyletic evolution when a population of a species progressively changes over time to become a new species
placebo a medicine or procedure that has no therapeutic effect, used as a control in testing new drugs
planet large object that orbits a star and does not produce its own light
planetary nebula ring of expanding gas caused by the outer layers of a star less than eight times the mass of our sun being thrown off into space
plastics synthetic substances capable of being moulded
plate tectonics theory describing the movement of parts of the Earth's crust, called plates, and explaining the events at the boundaries between the plates
point mutation a mutation at one particular point in the DNA sequence, such as a substitution or single base deletion or insertion
polyatomic ions another term for a molecular ions, in which a group of atoms have an overall charge
polyethylene a material formed from the monomer ethylene
polymerase chain reaction (PCR) a process which amplifies small amounts of DNA
polymerisation chemical reaction joining monomers in long chains to form a polymer
polymers molecules made of repeating subunits of monomers joined together in long chains
polyvinyl chloride polymer formed from the monomer vinyl chloride; also known as PVC
population members of one species living together in a particular place at the same time
position the location of an object
positrons positively charged electrons

potassium–argon dating a radiometric dating technique based on the measure ratio of potassium-40 to argon-40
potential energy energy that is stored due to the position or state of an object
precipitate solid product of a chemical reaction that is insoluble in water
precipitation reaction chemical reaction in which there is a water insoluble product
precise multiple measurements of the same investigation being close to each other
prenatal screening testing a fetus during pregnancy to detect any abnormalities
prevailing winds winds most frequently observed in each region of the Earth
prokaryotic cells cells that do not have a nucleus or other membrane-bound organelles; e.g. bacteria
proteins molecules, such as enzymes, haemoglobin and antibodies made up of amino acids
proton a positively charged particle found in the nucleus of an atom
protostar the final stage of development of a star in which the temperature is not quite high enough for nuclear fusion to occur
proximate rules govern the physical distance that is comfortable between people
pulsars a spinning neutron star that can be detected using radio telescopes
pulsating star star that periodically expands due to an increase in core temperature and then cools and contracts under gravity
punnett square a diagram used to predict the outcome of a genetic cross
quasars one of many extremely distant, very massive sources of high-energy radio-frequency electromagnetic radiation, of unknown structure
radiant heat heat transferred by radiation, such as from the Sun to the Earth
radio telescope a telescope that can detect radio waves from distant objects
radiometric dating a technique in which radioactive substances are used to calculate the age of rocks or dead plants and animals
random error an error that affects the precision of results
rate how a physical quantity changes with respect to time; also how fast an event happens; e.g. the speed of a reaction
reaction force acting in response to another force
recessive a trait (phenotype) that will only be expressed in the absence of the allele for the dominant trait
recombinant DNA a molecule of DNA that contains fragments from more than one source
recombinant DNA technology technology that can form DNA that does not exist naturally, by combining DNA sequences that would not normally occur together
red giant star in the late stage of its life in which helium in its core is fused to form carbon and other heavier elements
redox reaction chemical reaction involving oxidation and reduction; that is, electron transfer
redshift shift of lines of a spectral pattern towards the red end when the source is moving away from the observer
reduction chemical reaction involving the gain of electrons by a substance
reflectiveness being self-aware, open-minded and sometimes standing back and looking at the big picture
relative age age of a rock compared with the age of another rock
relative atomic mass a number that compares the mass of atoms to an agreed mass of a carbon-12 isotope
relative dating method of dating that determines the age of a rock layer by relating it to another layer using superposition and the fossils contained
relative referencing used in a spreadsheet when the cell address in the formula is changed
reliable data consistent data that is achieved when an investigation is replicated
remote sensing data collection about Earth's biosphere completed from space by devices such as satellites
replication repeating of an experiment to make sure you have collected reliable data
resilience the ability to tolerate feeling a little uncomfortable sometimes
resourcefulness taking responsible risks and using a range of appropriate learning tools and strategies
responsibility being able to manage yourself and your learning
restriction enzymes enzymes that cut DNA at specific base sequences (recognition sites)
restriction fragment length polymorphisms (RFLPs) variations in the lengths of DNA fragments in individuals with different alleles of a gene
retroposons segments of DNA that can break off a chromosome and paste themselves elsewhere in the genome

ribonucleic acid (RNA) a type of nucleic acid that contains ribose sugar
ribose the sugar found in nucleotides of RNA
ribosomal RNA (rRNA) a special type of RNA that forms the structure of ribosomes
ribosome organelle found in the cells of all organisms in which translation occurs
right something you feel that you are entitled to
risk assessment a document outlining the potential hazards of an experiment and providing protective measures to minimise risk
safety data sheet (SDS) a document containing important information about hazardous chemicals
salt one of the products of the reaction between an acid and a base
scalar quantity any quantity that is described by a magnitude, but no direction
scientific method a systematic approach to planning, undertaking research, and analysing data and observations
scientific notation a way of writing very large or small numbers, using power notation; e.g. 1.5×10^8 km
selective agents the different living (biotic) and non-living (abiotic) agents that influence the survival of organisms
selective pressures factors that contribute to selecting which variations will provide the individual with an increased chance of surviving over others
sex chromosomes chromosomes that determine the sex of an organism
sex-linked inheritance an inherited trait coded for by genes located on sex chromosomes
sexual reproduction reproduction that involves the joining together of male and female gametes
shells energy levels surrounding the nucleus of an atom into which electrons are arranged
single covalent bond a covalent bond involving the sharing of one pair of electrons
single nucleotide polymorphisms (SNPs) genetic differences between individuals that can result from single base changes in their DNA sequences
singularity a single point of immense energy present at the time of the Big Bang
sister chromatids identical chromatids on a replicated chromosome
smelting the production of a metal in its molten state
somatic cells cells of the body that are not sex cells
sonic motion detector device that sends out pulses of ultrasound at a frequency of about 40 kHz and then detects the reflected pulses from the moving object
speciation formation of new species
species taxonomic unit consisting of organisms capable of mating and producing viable and fertile offspring
species diversity the number of different species within an ecosystem
spectrum light from a source separated out into the sequence of colours, showing the different frequencies
speed a measure of the rate at which an object moves over a distance
sperm male reproductive cell
spontaneous mutation a mutation of DNA that cannot be explained or identified
Steady State theory a theory which states that there was no beginning to the universe and that the universe does not change in appearance
stratosphere the second layer of the atmosphere up to about 55 km above the Earth's surface, between the troposphere and the mesosphere
stromatolites layered rock structures formed in shallow water over long periods of time
structural formula a diagram showing the arrangement of atoms in a substance with covalent bonds drawn as dashes
substrate a molecule acted upon by an enzyme
supercomputers computers with the fastest processing capacity available
supergiant very large star that is expanding while running out of fuel, and will eventually explode
supernova huge explosion that happens at the end of the life cycle of supergiant stars
symbiotic a very close relationship between two organisms of different species
symbols one- or two-letter code(s) used for the elements
sympatric a type of speciation where populations are separated by a barrier that is not geographical
synthetic manufactured by people
systematic error an error (often due to equipment) that affects the accuracy of results
telomerase an enzyme involved in maintaining and repairing a telomere

telomere a cap of DNA on the tip of a chromosome that enables DNA to be replicated safely without losing valuable information

theory a well-supported explanation of a phenomenon based on facts that have been obtained through investigations, research and observations

thermoplastic plastics that soften when heated

thermosetting plastics that char when heated instead of softening

thrust forward push

transcription the process by which the genetic message in DNA is copied into a mRNA molecule

transfer RNA (tRNA) molecules located in the cytosol that transport specific amino acids to complementary mRNA codons in the ribosome

transgenic organism an organism with genetic information from another species in its genome

transition metal block a block of metallic elements in the middle of the periodic table

translation the process in which amino acids are joined in a ribosome to form a protein

transposition the ability of a gene to change position on the chromosome

transposons a section of chromosome that moves about the chromosome within a cell through the method of transposition

triple covalent bond a covalent bond involving the sharing of three pairs of electrons

triplet a sequence of three nucleotides in DNA that can code for an amino acid

trisomy a condition where there are three copies of a particular chromosome instead of two

troposphere the layer of the atmosphere closest to the Earth's surface, containing closely packed particles of air

ultraviolet radiation invisible radiation similar to light but with a slightly higher frequency and more energy

uniformitarianism theory a theory based on the concept that the Earth is changed by natural forces that occur gradually over time

valence electrons outer shell electrons involved in chemical reactions

valency the number of electrons that each atom needs to gain, lose or share to fill its outer shell

valid sound or true experiment that can be supported by other scientific investigations

values a deep commitment to a particular issue and serve as standards for decision making

variation differences between cells or organisms

vector quantity any quantity that is described by both magnitude and direction

velocity a measure of rate of change in position, with respect to time, described by a magnitude and direction

vestigial structures structures with no apparent function that are remnants from a past ancestor

wavelengths invisible radiation similar to light but with a slightly higher frequency and more energy

weight the force due to gravity on an object

weighted mean the average mass of an element that is calculated from the percentage of each isotope in nature

white dwarf the core remaining after a red giant has shed layers of gases

work transfer in energy that occurs when a force moves an object in the direction of the force

X-rays high energy electromagnetic waves that can be transmitted through solids and provide information about their structure

zeolites crystalline substances consisting of aluminium, silicon and oxygen that are used as catalysts to break up large molecules in crude oil

zygote a cell formed by the fusion of male and female reproductive cells

PERIODIC TABLE

	Alkali metals ↓ Group 1	Alkaline earth metals ↓ Group 2	Transition metals (Group 3—Group 12) Group 3	Group 4	Group 5	Group 6	Group 7	Group 8	Group 9
Period 1	1 Hydrogen **H** **1.0**								
Period 2	3 Lithium **Li** **6.9**	4 Beryllium **Be** **9.0**							
Period 3	11 Sodium **Na** **23.0**	12 Magnesium **Mg** **24.3**							
Period 4	19 Potassium **K** **39.1**	20 Calcium **Ca** **40.1**	21 Scandium **Sc** **45.0**	22 Titanium **Ti** **47.9**	23 Vanadium **V** **50.9**	24 Chromium **Cr** **52.0**	25 Manganese **Mn** **54.9**	26 Iron **Fe** **55.8**	27 Cobalt **Co** **58.9**
Period 5	37 Rubidium **Rb** **85.5**	38 Strontium **Sr** **87.6**	39 Yttrium **Y** **88.9**	40 Zirconium **Zr** **91.2**	41 Niobium **Nb** **92.9**	42 Molybdenum **Mo** **96.0**	43 Technetium **Tc** **(98)**	44 Ruthenium **Ru** **101.1**	45 Rhodium **Rh** **102.9**
Period 6	55 Caesium **Cs** **132.9**	56 Barium **Ba** **137.3**	57–71 Lanthanoids	72 Hafnium **Hf** **178.5**	73 Tantalum **Ta** **180.9**	74 Tungsten **W** **183.8**	75 Rhenium **Re** **186.2**	76 Osmium **Os** **190.2**	77 Iridium **Ir** **192.2**
Period 7	87 Francium **Fr** **(223)**	88 Radium **Ra** **(226)**	89–103 Actinoids	104 Rutherfordium **Rf** **(261)**	105 Dubnium **Db** **(262)**	106 Seaborgium **Sg** **(266)**	107 Bohrium **Bh** **(264)**	108 Hassium **Hs** **(267)**	109 Meitnerium **Mt** **(268)**

Period 1	1 Hydrogen **H** **1.0**	2 Helium **He** **4.0**				

Key
- 2 ← Atomic number
- Helium ← Name
- He ← Symbol
- 4.0 ← Relative atomic mass

- Alkali metal
- Alkaline earth metal
- Transition metal
- Lathanoids
- Actinoids
- Unknown chemical properties
- Post-transition metal
- Metalloid
- Reactive non-metal
- Halide
- Noble gas

Lanthanoids

57 Lanthanum **La** **138.9**	58 Cerium **Ce** **140.1**	59 Praseodymium **Pr** **140.9**	60 Neodymium **Nd** **144.2**	61 Promethium **Pm** **(145)**	62 Samarium **Sm** **150.4**	63 Europium **Eu** **152.0**

Actinoids

89 Actinium **Ac** **(227)**	90 Thorium **Th** **232.0**	91 Protactinium **Pa** **231.0**	92 Uranium **U** **238.0**	93 Neptunium **Np** **(237)**	94 Plutonium **Pu** **(244)**	95 Americium **Am** **(243)**

								Noble gases → Group 18
			Group 13	Non-metals → Group 14	Group 15	Group 16	Halogens → Group 17	2 Helium **He** **4.0**
			5 Boron **B** **10.8**	6 Carbon **C** **12.0**	7 Nitrogen **N** **14.0**	8 Oxygen **O** **16.0**	9 Fluorine **F** **19.0**	10 Neon **Ne** **20.2**
Group 10	Group 11	Group 12	13 Aluminium **Al** **27.0**	14 Silicon **Si** **28.1**	15 Phosphorus **P** **31.0**	16 Sulfur **S** **32.1**	17 Chlorine **Cl** **35.5**	18 Argon **Ar** **39.9**
28 Nickel **Ni** **58.7**	29 Copper **Cu** **63.5**	30 Zinc **Zn** **65.4**	31 Gallium **Ga** **69.7**	32 Germanium **Ge** **72.6**	33 Arsenic **As** **74.9**	34 Selenium **Se** **79.0**	35 Bromine **Br** **79.9**	36 Krypton **Kr** **83.8**
46 Palladium **Pd** **106.4**	47 Silver **Ag** **107.9**	48 Cadmium **Cd** **112.4**	49 Indium **In** **114.8**	50 Tin **Sn** **118.7**	51 Antimony **Sb** **121.8**	52 Tellurium **Te** **127.6**	53 Iodine **I** **126.9**	54 Xenon **Xe** **131.3**
78 Platinum **Pt** **195.1**	79 Gold **Au** **197.0**	80 Mercury **Hg** **200.6**	81 Thallium **Tl** **204.4**	82 Lead **Pb** **207.2**	83 Bismuth **Bi** **209.0**	84 Polonium **Po** **(210)**	85 Astatine **At** **(210)**	86 Radon **Rn** **(222)**
110 Darmstadtium **Ds** **(271)**	111 Roentgenium **Rg** **(272)**	112 Copernicium **Cn** **(285)**	113 Nihonium **Nh** **(280)**	114 Flerovium **Fl** **(289)**	115 Moscovium **Mc** **(289)**	116 Livermorium **Lv** **(292)**	117 Tennessine **Ts** **(294)**	118 Oganesson **Og** **(294)**

64 Gadolinium **Gd** **157.3**	65 Terbium **Tb** **158.9**	66 Dysprosium **Dy** **162.5**	67 Holmium **Ho** **164.9**	68 Erbium **Er** **167.3**	69 Thulium **Tm** **168.9**	70 Ytterbium **Yb** **173.1**	71 Lutetium **Lu** **175.0**

96 Curium **Cm** **(247)**	97 Berkelium **Bk** **(247)**	98 Californium **Cf** **(251)**	99 Einsteinium **Es** **(252)**	100 Fermium **Fm** **(257)**	101 Mendelevium **Md** **(258)**	102 Nobelium **No** **(259)**	103 Lawrencium **Lr** **(262)**

INDEX

A

abiotic factors, 216
absolute age, 243, 280
absolute dating, 243, 244, 280
absolute magnitude, 423, 447
absolute referencing, 48, 56
absolute zero, 435, 447
acceleration, 536, 576
  vs. deceleration, 538
accuracy/accurate, 31, 56
acid rain, 462, 513
action, 552, 576
activity series, 329, 347
adaptations, 198, 280
adaptive radiation, 223, 280
  definition, 223
agriculture, ethics in, 20
Agrobacterium tumefaciens, 157
alkali metals, 298, 347
alkaline earth metals, 298, 347
alleles, 124, 125, 176, 199, 280
  representing, 131
  reviewing, 131
allopatric, 222, 280
alloy, 327, 347
amber fossils, 241
amino acid, 85, 88, 176
amino acid sequences, 253–254
amniocentesis, 148, 176
amylase, 400, 406
analogous structures, 225, 280
analyse, 29, 56
ancestral storytelling, 256
angiosperms, 238, 280
animal testing, 20
anions, 315, 347
apparent magnitude, 423, 447
aqueous solutions, 319, 347, 360–361, 406
argument, 47, 56
artificial insemination, 202
artificial selection, 201, 280
asexual reproduction, 110, 176
astronomical objects, 418
astrophysics, refining theories in, 8
atmosphere, 454, 455, 513
atomic numbers, 296, 347
atoms, 297–298, 347
attitudes
  in science, 5–7
  through paralanguage, 7–8
autosomes, 69–70, 176
average speed, 522, 576

B

bacterial origins, 168
balancing equations, 357–358
bar graph, 33
barriers, 222
base-pairing rule, 79, 84
batteries, 379–380
beliefs, 4, 56
biased, 43, 56
Big Bang theory, 433–435, 447
Big Chill theory, 437, 447
Big Crunch theory, 437, 447
Big Rip theory, 437, 447
binomial nomenclature, 193
binomial system of nomenclature, 193, 280
biodiversity, 194, 196–203, 197, 270, 280, 453, 491, 513
  artificial insemination, 202
  artificial selection, 201
  biological implications, 488–490
  climate sensitivity, 488–490
  cloning, 202
  embryo screening, 202
  impact of, 491–494
  in-vitro fertilisation, 202
  oceans impact, 494–497
  reduced, 201–203
    consequences of, 203
biofuels, 389, 406
biogas, 389, 406
biogeography, 233–234, 280
  fossil evidence, 234
bioinformatics, 102, 176
biomass, 389, 406
biomes, 456, 513
biosphere, 454, 513
  atmosphere, 455
  hydrosphere, 455–456
  lithosphere, 456–457
biospherics, 502–506
biota, 454, 513
biotechnological revolution, 155
biotic factors, 216
black hole, 427, 447
blog, 25, 26, 56
blueshift, 429, 447
bonding electrons, 323, 347
branch of philosophy, 5
brittle, 300, 347

C

calibration, 32, 56
carbon cycle, 458–459
carbon dating, 244, 280
carbon dioxide, 499
carbon emissions, 476–478
carbon imprint fossil, 240
carrier, 125, 176
carrier testing, 147
cast fossil, 240
catalase, 400, 406
catalysed reactions
  everyday, 399
  in industry, 398–399
  living things, 400
catalyst, 398, 406
catastrophism, 207, 280
cations, 315, 347
cell cycle, stages, 112
cell division, 71–73
  chromosomes, 110–111
  deoxyribonucleic acid, 110–111
  dividing to multiply through, 110–117
  fertilisation, 116
  in eukaryotes, 110
  meiosis, 113
  meiosis mix-up and variation, 115–116
  mitosis, 111–112
  nucleus, 110–111
  observing, 112–113
  types of, 110
cell references, 48
cells, 176
  and cell division, 71–73
  definition, 67
  sex, 72
  somatic, 71–72
  types of, 71–73
cellular respiration, 458, 476–477, 513
centromere, 69, 176
char, 395, 406
Chargaff's rule, 79, 84, 176
chemical equations, 356–360
chemical patterns
  atoms, 297–298
  educated guess, 295–296

elements, 291, 298
metalloids, 300
metals, 299
non-metals, 300
patterns emerge, 293–295
periodic table, 293
sub-atomic particles, 296–297
trend, 303–304
chemical potential energy, 558, 576
chemical reactions
batteries, 379–380
catalysed reactions, 398–400
chemical equations, 356–360
classification, 372
combination reactions, 375
combustion reactions, 374
corrosion, 373
dangerous goods, 366–368
decomposition, 374–375
displacement reactions, 373–374
flavour fountain, 404
fuels and hydrocarbons, 386–392
health hazard, 366
pharmaceuticals synthesis, 376–377
photochromic reactions, 376
polymers, 392–397
precipitation reactions
aqueous solutions, 360–361
conservation of mass, 364
precipitates, 361–362
producing salts, 382–383
reaction rate, 397–398
redox reactions, 372
safety data sheets, 369–370
science inquiry, 355
chlorofluorocarbons (CFCs), 461
chlorophyll, 386, 406
chloroplasts, 168, 270, 272, 280
chorionic villus sampling (CVS), 148, 176
chromatid, 69, 176
chromosomal mutations, 97–98
chromosomes, 67–71, 104, 110–111, 176, 199, 280
autosomes, 69
counting, 111
definition, 68
genome map of, 105
karyotypes, 70
more than one type, 69
sex, 70
structure of, 68
types of, 69
classification, 192–194
binomial nomenclature, 193
can change, 192
changing tides of, 192–193
five-kingdom model of, 192
species, 194
systems, 192
climate change
and holobionts, 164
biodiversity, 453
biological implications, 488–490
climate sensitivity, 488–490
impact of, 491–494
climate models, 482–485
global warming, 485–486
greenhouse effect, 475–482
ocean currents, 470–472
wind, 472–473
climate models, 482–485
climate patterns
climate change, 470–473
earth's climate, 468–470
climate science, 486
climate sensitivity, 489, 513
clones, 111, 176
cloning, 159, 202
co-polymers, 393, 406
coal, 387, 406
coding of nuclear DNA, 165
codominance, 127
codon, 88, 89, 176
coevolution, 223, 225, 280
combination reactions, 375, 406
combustion reactions, 374, 406
comparative anatomy, 249–250, 280
definition, 249
homologous structures, 249
comparative embryology, 249, 250–251, 280
competition, 216
complementary base pairs, 84, 176
complete dominance, 125, 176
conductors, 299, 347
conservation of mass, 364
constellations, 416–417, 447
continental drift, 232, 280
control, 29, 56
need for, 29
controlled variables, 28, 29, 56
convection currents, 472, 513
convergent evolution, 223, 224–225, 280
cool solutions
carbon dioxide, 499
Kyoto Protocol, 501–502
methane emissions, animals, 500
sustainable forests, 499–500
corrosion, 373, 406
cosmic microwave background radiation, 435
cosmology, 433, 447
covalent bond, 321, 347
electron dots, 322–324
in water, 321–322
properties of, 324–325
covalent compounds, 323, 347
CRISPR, 161
concerns, 161
CRISPR-Cas9, 160–161
crossing over, 199, 280
crosslinks, 395, 406
crumple zones, 570, 576
cystic fibrosis (CF), 104, 133, 147
cytochrome, 253
cytogenetics, 166, 176

D

dangerous goods, 366–368, 406
dark energy, 444, 447
data logger, 51–53
in endothermic and exothermic reactions, 52, 53
citric acid and baking soda, 52
databases, 53
dating fossils, 243–244
deceleration, 537, 576
vs. acceleration, 538
decomposition reactions, 374–375, 406
deforestation, 263, 280, 460–461, 513
degrees of dominance, 127
Denisovans, 260
deoxyribonucleic acid (DNA), 67–71, 106, 176
and genome, interwoven stories of, 163–168
and proteins, 85
carrier of genetic material, 78
cell division, 110–111
Chargaff's rule, 79
code, unlocking, 83–91, 84–85
ladder, stepping down, 83–84
nitrogenous bases in pairs, 84
precious proteins, 90
ribonucleic acid, 85–86
transcription process, 87–88
translation process, 86, 88–90
universal genetic code, 83
definition, 67
double helix, 80
extracting, 73–74
learning about, 77
metaphors and, 87
model, 81
nucleotides, 78
reading process, 86
replication, 94

structure, 68
discovering, 77–80
understanding, 79–80
universal genetic code, 83
deoxyribose, 78, 176
dependent variable, 28, 56
Descartes' theory, 9–10
descriptive name, 193
desertification, 461, 513
diploid, 111, 176
displacement, 525, 526, 576
displacement reactions, 327, 347, 373–374, 406
distance, 526
calculation, 524–525
divergent evolution, 222, 223–224, 280
divided bar charts, 33
DNA chips, 150
DNA fingerprinting, 150
DNA hybridisation, 252, 280
definition, 252
DNA ligases, 156, 176
DNA microarrays, 151
DNA profiling, 150
DNA replication, 94, 114, 176
DNA sequences, 102, 251–252
Doha Amendment, 501, 513
dominance, 176
degrees of, 127
traits, 124–125
types of, 127
Doppler effect, 532, 576
double covalent bond, 323, 347
drawing conclusions, 41
using secondary sources to, 42–44
drug trials, 18
ductile, 299, 347
duet rule, 314, 347
duties, 13, 56
vs. goals, 14

E

Earth's climate
land features, 470
radiant heat, 470
Sun energy reaching the surface, 468–469
Earth's cycles
carbon cycle, 458–459
human impact, 460–462
nitrogen cycle, 459
phosphorus cycle, 460
ecliptic, 416, 447
ecological diversity, 493
ecosystems, 197, 280
and species, 194
efficiency, 562, 576
Einstein's theory, 10
of relativity, 8
elastic potential energy, 558
electric cells, 379, 406
electrical potential energy, 558, 576
electrolysis, 381, 406
metals through, 380
electromagnetic radiation, 439, 447
electron configuration, 307, 347
electron dot diagrams, 322–324, 347
electron shell diagram, 307, 347
electron transfer, 372, 406
electronic database, 53
electrons, 296, 347
configuration, 308, 347
shells of, 307–308
upwardly mobile, 311
electrostatic attraction, 317, 347
electrovalency, 337, 347
elementary, 333–334
elements, 291, 298, 347
embryo screening, 202
embryos, 147
emigration, 201, 280
endonucleases, 156
endosymbiosis, 270, 280
endosymbiotic theory, 168, 270, 280
of evolution, 270–272
energy, 557, 576
kinetic energy, 559–560
potential energy, 558–559
swinging pendulums, 564
systems and efficiency, 562–564
ups and downs, 562
work, 556
enhanced greenhouse effect, 475, 513
environmental factors, 121
enzymes, 90, 398, 406
epigenetics, 106–107, 176
ePlants, 238
equation, 406
eras, 229, 280
errors, 34
in code, 95–98
ethanol, 390, 406
ethics, 13–21, 15–16, 56
definition, 15
in agriculture, 20
key principles in, 16, 55
scientific research and, 16
eukaryotes, cell division in, 110
eukaryotic cells, 270, 280
eukaryotic unicellular organisms, 111
evolution, 194, 280
and speciation, 221–225
biodiversity, 196–203
genetic diversity, 197–198
mutation, 198
biogeography, 233–234
fossil evidence, 234
classification *see* classification
convergent, 223, 224–225
endosymbiotic theory of, 270–272
exploring extinction, 262–267
fossils, 239–245
geological time, 229–231
history, 207–211
mechanism for, 213–214
more evidence for, 249
comparative anatomy, 249–250
comparative embryology, 250–251
molecular biology, 251–254
vestigial structures, 249–250
natural selection, 213–219 *see also* natural selection
origin of species, 256–260
ownership, 207
patterns of, 222–225
plant, 237–238
revolution, 206–211
science inquiry, 189
tapestries within biosphere, 269–272
theory of, 206
excited state, 311, 347
exons, 87
extinction, 203, 262, 280, 491, 513
case studies of, 265–267
link between evolution and, 262
mass, 262
preventing, 265
species disappearing, 263–265
eyes on universe
accelerating expansion, 443
in orbit, 440–442
radio waves, 439–440
telescope, 443–444

F

fair testing, 29, 56
falsification, 5, 56
fault, 243, 280
favourable variations, 215
fermentation, 390, 406
fertilisation, 72, 116, 118, 176
five-kingdom model of classification, 192
flame test, 311, 347
fluorescent-dyed chromosomes, 70
fold, 243, 280
footprints fossil, 241

force, 541, 576
formatting cells, 48
formulae
chemical id, 333
covalent compounds, 335–336
elementary, 333–334
ionic compounds, 337–340
of compounds, 334
valency, 334–335
fossil fuels, 386, 406, 477
fossils, 208, 239–245, 280
dating, 243–244
evidence, 234
formation, 242
picturing, 241
telling tales, 245
types of, 240
fraction, 388, 406
fractional distillation, 387, 406
frameshift mutations, 97
frequency, 532, 577
functions, 47, 56
spreadsheets using, 47

G

galaxies, 417, 427, 447
retreating, 429–430
galvanised, 373, 406
gametes, 71, 176, 199, 280
gantt charts, 275
gas fuel, 386
gel electrophoresis, 157, 176
gender-determining factors, 117
gene, 176
flow, 201
pools, 200
gene cloning, 159
gene flow, 200, 280
gene guns, 157
gene pool, 200, 280, 491, 513
gene probes, 150
gene therapy, 160–161, 176
genes, 67–71, 91
and deoxyribonucleic acid *see* deoxyribonucleic acid
autosomes, 69–70
biotechnological tools to genome, 155–162
biotechnological revolution, 155
science fiction, 155
cell division, 71–73
cells, 67
changing code through mutations, 94–99
DNA replication, 94
errors in code, 95–98
mutagenic agents, 94
chromosomes, 67–71
coding and non-coding of nuclear DNA, 165
definition, 68
epigenetics, 106–107
expression of, 107
genetic sequences, 101–107
genetic testing *see* genetic testing
genome, 101–107
genome maps, 104
interpreting pedigree charts, 139–143
mixing, 130
predicting inheritance, 130–136
Punnett squares, 130–136
creating, 132–133
for incomplete dominance and multiple alleles, 134–135
predicting possibilities, 131
reviewing alleles, 131
to show sex-linked inheritance, 135
technology, 158–160
through genetic testing, 146–152
to next generation, passing on, 121–128
carrier, 125
genetics database, 122–123
mix and match, 125
one generation to next, 121
product of chance, 123–124
recessive and dominant traits, 124–125
genetic ancestry testing, 152
genetic diversity, 197–198, 280, 491
causes of, 197
genetic drift, 200, 280
genetic engineering, 155–157, 176
definition, 155
different tools in, 156
tools and techniques, 155–157
genetic engineers, 155, 157, 176
genetic genealogy, 152, 176
genetic modification (GM), 20, 56
genetic testing, 146–149
carrier testing, 147
genes through, 146–152
genetic ancestry testing, 152
implications of, 151–152
newborn screening, 148
predictive testing, 149
preimplantation testing, 147
prenatal screening, 147, 148
tools for, 150–151
genetic variation, 164
genetically modified organisms (GMO), 158, 176
genetics, 121, 176
counselling, 149
database, 122–123
disorders, 142
screening tests for, 149
inheritance, 133
manipulation techniques, 158
science fiction and, 156
sequences, exploring patterns in, 101–107
genome, 91, 161, 176
biotechnological tools to, 155–162
definition, 103
DNA sequencing, 102
epigenetics, 106–107
exploring patterns in, 101–107
Human Genome Project, 103
interwoven stories of DNA and, 163–168
bacterial origins, 168
hologenome theory of evolution, 163–164
viruses and jumping genes, 166–167
sequencing, 104
genome maps, 104, 176
of chromosomes, 105
genomics, 176
definition, 103
Human Genome Project, 103
genotype, 121, 125, 143, 176
genus, and descriptive name, 193
geological time, 229–231
moving plates, 231–232
Pangaea to Gondwana, 232
geosequestration, 499, 513
global positioning system (GPS), 532, 577
global systems
biosphere, 454–457
earth's cycles, 458–460
human impact, earth's cycles, 460–462
science inquiry, 453
global warming, 475, 485–486, 513
goals, 13, 56
duties *vs.,* 14
Gondwana, 232, 280
gradualism, 207, 280
graphing variables, 32–33
graphs, 32–33
tables, 32
graphs, 33
spreadsheet, 48–49
types of, 33

gravitational potential energy, 558, 577
great debate, 435
greenhouse effect, 475, 513
  carbon emissions, 476–478
  cause, 475–476
  methane, 478–479
  ozone, 479–481
  problem, 475
greenhouse gases, 475, 513
ground state, 311, 347
groups, 347, 594
gymnosperms, 237, 280

H

haemoglobin, 90
haemophilia, 135–136
half-life, 244, 280
halogens, 298, 347
haploid, 72, 111, 176
haplotype map, 106
harmonograms, 275
hazardous substances, 366, 368–369, 406
heel prick test, 148
Helicobacter pylori, 17
heterozygous, 125, 176
HGP *see* Human Genome Project
histograms, 33
histones, 110
holobionts, 164, 176
  climate change and, 164
hologenome, 164, 176
  theory of evolution, 163–164
Homo antecessor, 260
homologous, 69, 176
homologous chromosomes, 115
homologous structures, 224, 281
homology, 249, 281
homozygous, 125, 176
homozygous dominant, 125, 176
homozygous recessive, 125, 176
hubble space telescope, 442
human chromosomes, 70
human endogenous retroviruses (HERVs), 166
human errors, 34, 56
Human Genome Project (HGP), 103
human immunodeficiency virus (HIV), 166
human population, 461
hunting, 264
hydrocarbons, 374, 406
hydrogen bonds, 79, 84
hydrosphere, 454, 455–456, 513

I

ice cores, 477, 513
immigration, 201, 281
in-vitro fertilisation (IVF), 202
incomplete dominance, 127, 134–135
independent assortment, 115–116, 199
independent variable, 28, 29, 56
induced mutation, 94, 176
inductionism, 5, 56
industrial wastes, 462
inertia, 546, 577
infra-red radiation, 442, 447
inheritance, 121, 176
  diseases, 141–142
  naming, 140–141
  of different traits, 142
  seeds of, 209
  types of, 140
instantaneous speed, 530, 577
International HapMap Project, 106
International Space Station (ISS), 441
interpreting pedigree charts, 139–143
introduced species, 263, 281
introns, 87
investigating science
  and ethics, 13–21
    animal testing, 20
    difficult decisions, 13
    goals and rights, 13
    in agriculture, 20
    needs and duties, 14
  data logger *see* data logger
  databases, 53
  designing and conducting, 23–35
    experiment, 29–30
    formulating a question, 27–28
    four Rs, 25
    getting approval, 30–31
    investigations and gathering data, 31–32
    keeping records, 25–26
    planning, 23–25
    scientific method, 23, 24
    variables, aim and hypothesis using, 28–29
  medical research, 17–19
  nuclear weapons, 2
  paralanguage, communicating attitudes through, 7–8
  refinement of theories, 8–11
  sample scientific, 39–41
    being critical, 41
    data analysing, 40–41
    drawing conclusions, 41
    muddy water, 39–40
  shifting tides, 11
  thinking flexibly, 4–13
  using spreadsheets *see* spreadsheets
ionic bond, 317, 347
  shell structure, 314
ionic compound, 317, 347
ionic compounds, 361, 406
ions, 315, 348
isotopes, 244, 281, 297, 348

J

judgements, 4, 56
  making, 4–5
jumping genes, 166, 167

K

karyotype, 70, 176
  with chromosomal abnormalities, 98
kinetic energy, 559–560, 577
kinetochore, 69, 176
kleptoplasts, 272, 281
kleptoplasty, 272, 281
Kyoto Protocol, 501–502, 513

L

landfills, 475, 513
language of understanding, 7
last universal common ancestor (LUCA), 189, 190–191
lattice, 318, 348
Laurasia, 232, 281
Law of Conservation of Energy, 561, 577
lenses, 5
less favourable variations, 215
Lewis structures, 322
light gates, 531, 577
light-year, 416, 447
linkage analysis, 104, 177
liquid fuel, 387–388
lithosphere, 454, 456–457, 513
locus, 177
  definition, 68
logbook, 25, 56
  online, 25–26
LUCA *see* last universal common ancestor
lustre, 299, 348

M

magnetic field, 532, 577
magnitude, 525, 577
  colour and brightness, 423–424
  red giants, 424–425
main sequence, 424, 447
malaria, 98–99
malleable, 299, 348
Maslow's hierarchy of needs, 14
mass, 541, 542, 577
mass extinctions, 262, 263, 493–494

mass number, 296, 348
maternal chromosomes, 115, 116, 123, 177
MDR TB *see* multidrug-resistant tuberculosis
medical research, 17–19
  applications of, 19
  drug trials, 18
  taking risks, 17
meiosis, 72, 110, 113, 177, 199, 281
  mix-up and variation, 115–116
meiosis I, 114
meiosis II, 114
meniscus, 32, 56
messenger RNA (mRNA), 86, 87, 88, 177
metagenomics, 500
metalloids, 299, 300, 348
metals, 299, 348
  reactivity of, 326–329
metaphors, 87
methane, 478–479
methane emissions, animals, 500
Milky Way galaxy, 427, 447
mineral ores, 326, 348
mining, 461
missense mutations, 96
mitochondria, 168, 270, 281
mitochondrial DNA (mtDNA), 168
mitosis, 71, 73, 110, 111–112, 177
mobile electrons, 311
Modified Newtonian Dynamics (MoND) theory, 8
molecular biology, 249, 251–254, 281
  amino acid sequences, 253–254
  DNA hybridisation, 252
  DNA sequences, 251–252
molecular clock, 253–254, 281
molecular formula, 334, 348
molecular genetics, 105, 177
molecular ions, 338, 348
molecular markers, 105
molecules, 321, 348
monohybrid ratio, 126, 177
monomers, 83, 177, 392–393, 407
monosomy, 71, 177
Montreal Protocol, 480, 513
motion detectors, 531
mould fossil, 240
moving plates, 231–232
multidrug-resistant tuberculosis (MDR TB), 217
multiple alleles, 134–135
mutagen, 94, 177
mutagenic agents, 94–95
mutations, 177, 198, 217, 270, 281
  adaptations, 198
  changing code through, 94–99
  chromosomal mutations, 97–98
  definition, 94, 198
  DNA replication, 94
  frameshift mutations, 97
  in sickle-cell anaemia, 96, 97
  inherited, 99
  point mutations, 96–97
  spray resistance, 98
  substitution mutations, 96–97
  unite, 98
My Life: A Record of Events and Opinions (Wallace), 210
Mycobacterium tuberculosis, 217
mysterious universe
  Big Bang, 433–435
  changing universe, 429–432
  ever end, 437
  eyes, 439–444
  great debate, 435–436
  mapping the universe, 436–437
  night sky, 416–421
  science inquiry, 415
  stars, 421–429
  Steady State theory, 435

N

natural selection, 200, 213–219, 281
  board game, 277
  cartoon creation, 219
  modelling, 218–219
  process of, 214
  theory, 211
    competition, 216
    resistant bugs and bunnies, 217–218
    selection, 215–216
    tales of resistance, 216–218
    variation, 215
nebulae, 417, 447
needs, 14, 56
net force, 543, 577
network lattices, 321, 348
neutralisation reactions, 382–383
neutron star, 427, 447
neutrons, 296, 348
newborn screening, 148
newton, 541, 577
Newton's first law, 544–545
  and inertia, 545–546
Newton's First Law of Motion, 545, 577
Newton's laws, 544
Newton's Second Law of Motion, 549, 577
  in action, 549–550
Newton's Third Law of Motion, 552–553, 577
Newton's theory, 9–10
night sky, constellations, 416–417
nitrogen cycle, 459
nitrogenous bases, 78, 177
  in pairs, 84
noble gases, 298, 348
non-bonding pairs, 323, 348
non-coding of nuclear DNA, 165
non-homologous, 69
non-invasive prenatal testing (NIPT), 148
non-metals, 299, 300, 348
non-verbal communication, 7
nonsense mutations, 96
nuclear DNA, coding and non-coding of, 165
nuclear energy, 558, 577
nuclear fusion, 422, 447
nuclear reactions, 434, 447
nuclear transfer cloning, 160
nuclei of cells, 110
nucleic acids, 83, 85, 177
nucleotides, 78, 83–84, 84, 85, 177
nucleus, 67, 110–111, 177, 296, 348
nylon, 393, 407

O

ocean currents, 470–472
octet rule, 314, 348
OneNote, 25
online logbook, 25–26
opinions, 4, 56
  in science, 5–7
organisms, 67, 110, 193, 221
  embryonic stages of, 250
ova, 72, 177
ownership, 207
oxidation, 372, 407
oxygen, 270
ozone, 479–481
ozone layer, 455, 513

P

palaeontology, 208, 281
paleoclimates, 483–485, 513
palmaris longus muscle, 250
Pangaea, 232, 281
paradigms, 5, 56
paralanguage, 56
  communicating attitudes, 7–8
  definition, 7
parallax, 418, 447
parallax errors, 35, 56
Paris Agreement, 502, 513
partial dominance, 127

paternal chromosomes, 115, 116, 123, 177
patterns emerge, 293–295
PCR *see* polymerase chain reaction
pedigree chart, 177
pedigree charts
aspects of, 139
definition, 139
interpreting, 139–143
naming inheritance, 140–143
to determine genotypes, 143
peer-reviewed, 43, 56
perforin, 168
periodic law, 348, 594
periodic table, 293, 348
periods, 229, 281, 348, 594
permafrost, 478, 513
petrified fossil, 240
pH meter, 32
pharmaceuticals synthesis, 376–377
phenotypes, 121, 177
environment affect, 121–122
heterozygote, 127
phosphorus cycle, 460
photochromic reactions, 376, 407
photosynthesis, 386, 407, 458, 476–477, 513
phyletic evolution, 222, 281
physical (body) fossils, 240
pie charts, 33
placebos, 18, 56
planetary nebula, 426, 447
planets, 417, 447
plant evolution, 237–238
plastics, 392, 407
plate tectonics, 229, 231, 281
evidence, 232–233
theory of, 233
point mutations, 96, 177
definition, 96
frameshift mutations, 97
substitution mutations, 96–97
types of, 96–97
polyatomic ions, 338
polyethylene, 393, 407
polymerase chain reaction (PCR), 105, 106, 157, 177
polymerisation reactions, 393, 407
polymers, 83, 177, 392, 407
co-polymers, 393
monomers, 392–393
plastics, 392
synthetic, 393
versatile, 394
polypeptides, 88, 90
polyvinyl chloride, 393, 407
populations, 194, 281
position, 525, 577
position-time graphs, 527–528
positrons, 434, 447
potassium–argon dating, 244, 281
potential energy, 558–559, 577
precious proteins, 90
precipitates, 361–362, 407
precipitation reactions, 362, 407
aqueous solutions, 360–361
conservation of mass, 364
precipitates, 361–362
precise, 56
precision, 31
choosing equipment for, 32
predicting inheritance, 130–136
predictive testing, 149
preimplantation testing, 147
prenatal screening, 148, 177
prevailing winds, 473, 513
primates, 257–258
priority grid, 171
producing salts, 382–383
prokaryotes, 269–270
prokaryotic cells, 270, 281
protein assassin, 168
protein synthesis, 86, 90
proteins, 83, 85, 90, 177
protons, 296, 348
protostar, 422, 447
proximate rules, 5, 56
pulsars, 440, 447
pulsating star, 424, 447
Punnett squares, 130–136, 177
creating, 132–133
definition, 131
for incomplete dominance and multiple alleles, 134–135
predicting possibilities, 131
reviewing alleles, 131
to show sex-linked inheritance, 135

Q

quagga, 266
quasars, 440, 447

R

radiant heat, 470, 513
radio telescopes, 439, 447
radio waves, 439–440
radiometric dating, 244, 281
random error, 35, 56
rate, 397, 407, 522, 577
reaction, 552, 577
reaction rate, 397–398
recessive, 124–125, 177
recombinant DNA technology, 156, 158, 177
records
keeping, 25–26
writing your, 34–35
red giants, 424–425, 447
red shift, 429, 435, 447
redox reactions, 372, 407
reduction, 372, 407
refinement of theories, 8–11
in astrophysics, 8
reflectiveness, 25, 56
relative age, 243, 281
relative atomic mass, 296, 348
relative dating, 243, 281
relative referencing, 48, 56
relativity theory, 10
reliable data, 30, 56
reliable experiment, 30
remote sensing, 481, 513
replication, 30, 56
resilience, 25, 56
resistance
bacteria, 217
bugs and bunnies, 217–218
tales of, 216–218
resourcefulness, 25, 56
responsibility, 25, 56
restriction enzymes, 156, 177
restriction fragment length polymorphisms (RFLPs), 105, 177
retroposons, 167, 177
retroviruses, 166
RFLPs *see* restriction fragment length polymorphisms
ribonucleic acid (RNA), 85–86, 177
ribose, 85, 177
ribosomal RNA (rRNA), 86, 177
ribosome, 86, 88, 177
rights, 13, 57
risk assessment, 31, 57, 369–370, 407
RNA polymerase, 87
rRNA *see* ribosomal RNA

S

safety data sheets (SDS), 369–370, 407
safety devices
forces shaped our evolution, 567
forces shaped our technology, 568
salt, 382, 407
sample scientific investigation, 39–41
scalar quantity, 525, 577
scatterplot, 33
science
and ethics, 13–21
attitudes and opinions in, 5–7
science fiction, 155, 156

scientific method, 23, 57
scientific notation, 416, 447
scientific research, 16
screening tests for genetic disorders, 149
secondary sources
  ensuring validity in, 42
  evidence reliable, 43
  to draw conclusion, 42–44
selection, 214, 215–216
selective agents, 215, 281
selective pressures, 215, 281
sex cells, 72
sex chromosomes, 69, 70, 116, 177
  types of, 69
sex-linked inheritance, 130, 135, 177
sexual reproduction, 110, 177
shells, 307, 348
sickle-cell mutation, 96, 98–99
silent mutations, 96
single covalent bond, 323, 348
single nucleotide polymorphisms (SNPs), 106, 177
singularity, 434, 447
sister chromatids, 69, 177
smelting, 327, 348
SNPs *see* single nucleotide polymorphisms
solid fuel, 387
somatic cells, 69, 71–72, 73, 111, 177
sonic motion detectors, 531, 577
special relativity, 10
speciation, 221–225, 281
  analogous structures, 225
  coevolution, 225
  definition, 221
  formation of new species, 221–222
  patterns of evolution, 222–225
species, 193, 194, 281
  current definition of, 194
  disappearing, 263–265
  formation of new, 221–222
  historical definitions of, 194
  introduced, 263
  origin of, 256–260
    ancestral storytelling, 256
    changing views, 257
    missing link, 258–260
    primates, 257–258
  variations within, 197
species diversity, 197, 281, 491–492
spectrum, 429, 447
speed, 522, 526, 577
  calculation, 522–523
  direction matters, 525–526
  global positioning system, 532
  motion detectors, 531
  speedometers, 532
  ticker timers, 530–531
  track of, 530
  units of, 523–524
speedometers, 532
sperm, 72, 177
spontaneous mutation, 94, 177
spray resistance, 98
spreadsheets, 45–49
  advantages of, 45
  copying cells, 47–48
  creating formulae, 46–47
  elements, 45, 46
  entering data into cells, 45
  formatting cells, 48
  graphics, 48–49
  mathematical operations in, 46
  using functions, 47
stars
  come and go, 421–422
  death of, 426–427
  family of, 422
  galaxies, 427
  magnitude, 423–425
  spectra of, 429
statistical genetics, 105
Steady State theory, 433, 435, 447
stomach ulcer, 17
strain energy, 558
stratosphere, 455, 513
stromatolites, 236, 281
structural formula, 323, 348
substitution mutations, 96–97
substrates, 400, 407
supercomputers, 442, 447
supergiants, 426, 447
supernova, 426, 447
sustainable forests, 499–500
swinging pendulums, 564
symbionts, 163
symbiotic, 177
symbiotic relationship, 163
symbiotic superpowers, 272
symbols, 296, 348
sympatric, 222, 281
synthetic materials, 392, 407
synthetic polymers, 393, 407
systematic error, 34, 57

T

tables, 32
telomerase, 72–73, 177
telomere, 69, 177
TGN1412, 18
theory, 8, 57
  definition, 8
theory of evolution, 206
  endosymbiotic, 270–272
thermoplastic polymers, 395, 407
thermosetting polymers, 395, 407
thrust, 544, 577
thylacines, 266–267
ticker timers, 530–531
time, calculation, 524–525
trace fossils, 240
transcription, 177
transcription process, 86, 87–88
  steps of, 87
transfer RNA (tRNA), 86, 88, 90, 178
transgenic organism, 158, 178
transition metal block, 298, 348
translation, 178
translation process, 86, 88–90
transposition, 166, 178
transposons, 166, 167, 178
travel, 462
trend, 303–304
triple covalent bond, 323, 348
triple covalent bonds, 323
triplet, 84, 85, 178
trisomy, 71, 178
troposphere, 455, 513

U

ultraviolet radiation, 442, 447
uniformitarianism theory, 208, 281
universal genetic code, 83, 251
unlocking DNA codes, 83–91

V

valence electrons, 309, 348
valency, 334, 348
  formulae, 334
valid, 29, 57
values, 4, 57
variables, 28
  aim, 28
  hypothesis, 28–29
variations, 115, 124, 178, 188, 214, 281
  adaptations, 198
  between individuals, 199
  biodiversity and, 196–203
  causes of, 198
  definition, 197
  favourable, 215
  in genetic diversity, 203
  in humans, 197
  modelling, 199
  mutation, 198
  theory of natural selection, 215
  within populations, 200–201
  within species, 197
vector quantity, 525, 577
vectors, 157

velocity, 522, 526, 577
velocity-time graphs, 528
versatile polymers, 394
vestigial structures, 249–250, 281

W

wavelengths, 429, 447
weight, 542, 577
weighted mean, 297, 348
white dwarfs, 426, 447
whole organism fossil, 241
wind, 472–473
work, 556, 577

X

X-rays, 442, 447

Y

yesterday's plants, 236–238
  first findings, 236

Z

zeolites, 399, 407
zygote, 72, 116, 178